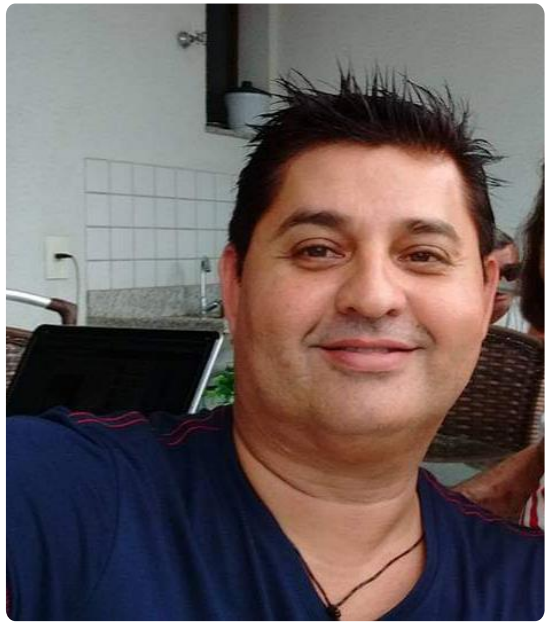

Fatec Jales
English III
Prof. Msc. Carlos Alberto

Time Zone

Unit 5

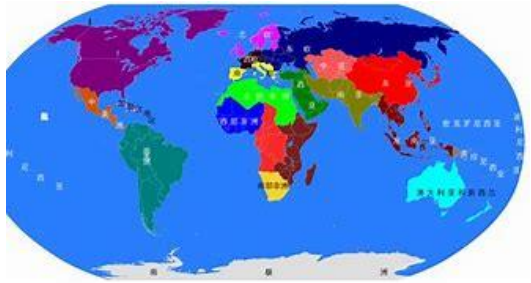

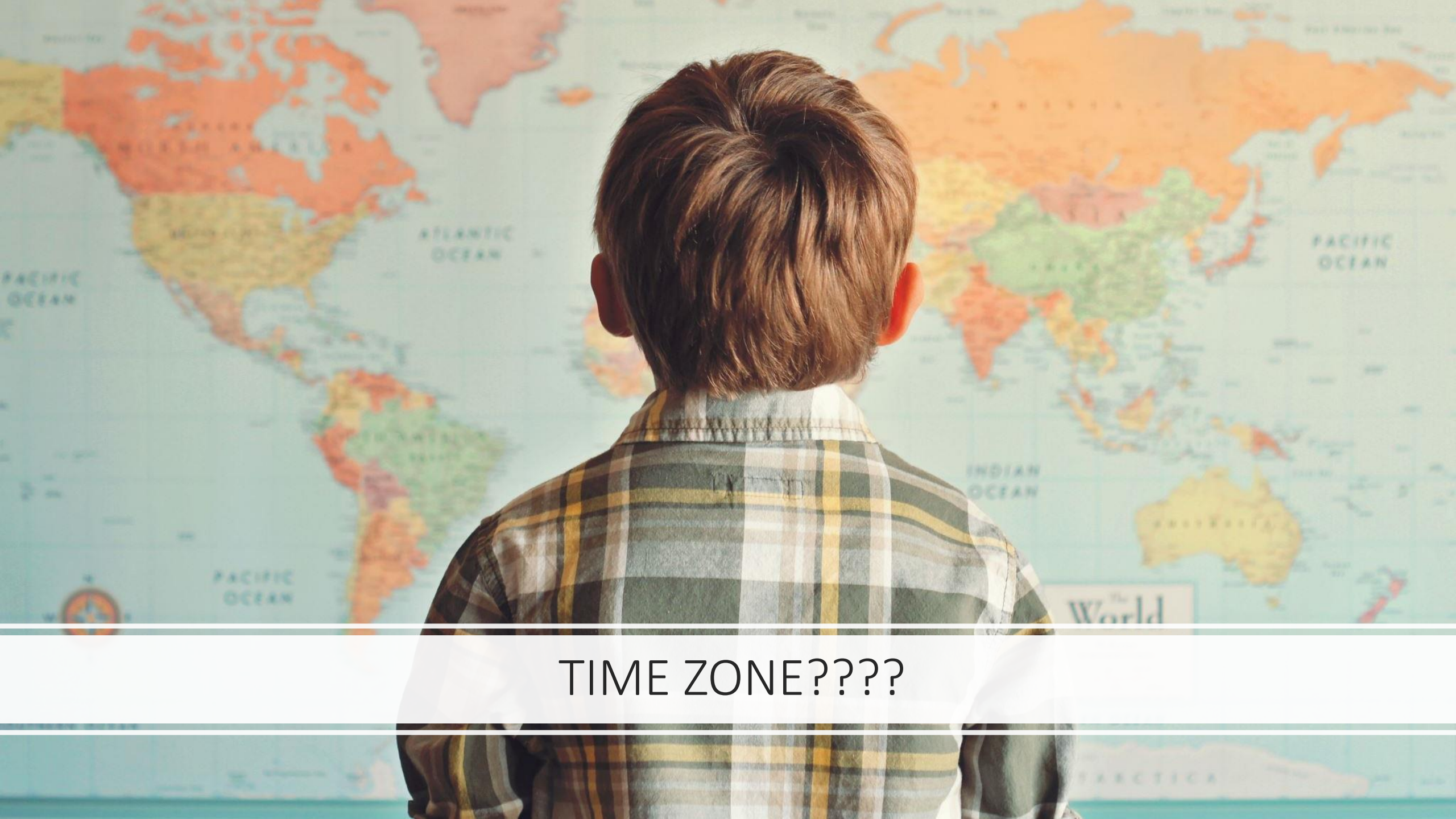
ATLANTIC OCEAN
PACIFIC OCEAN
PACIFIC OCEAN
INDIAN OCEAN
PACIFIC OCEAN
World

TIME ZONE????

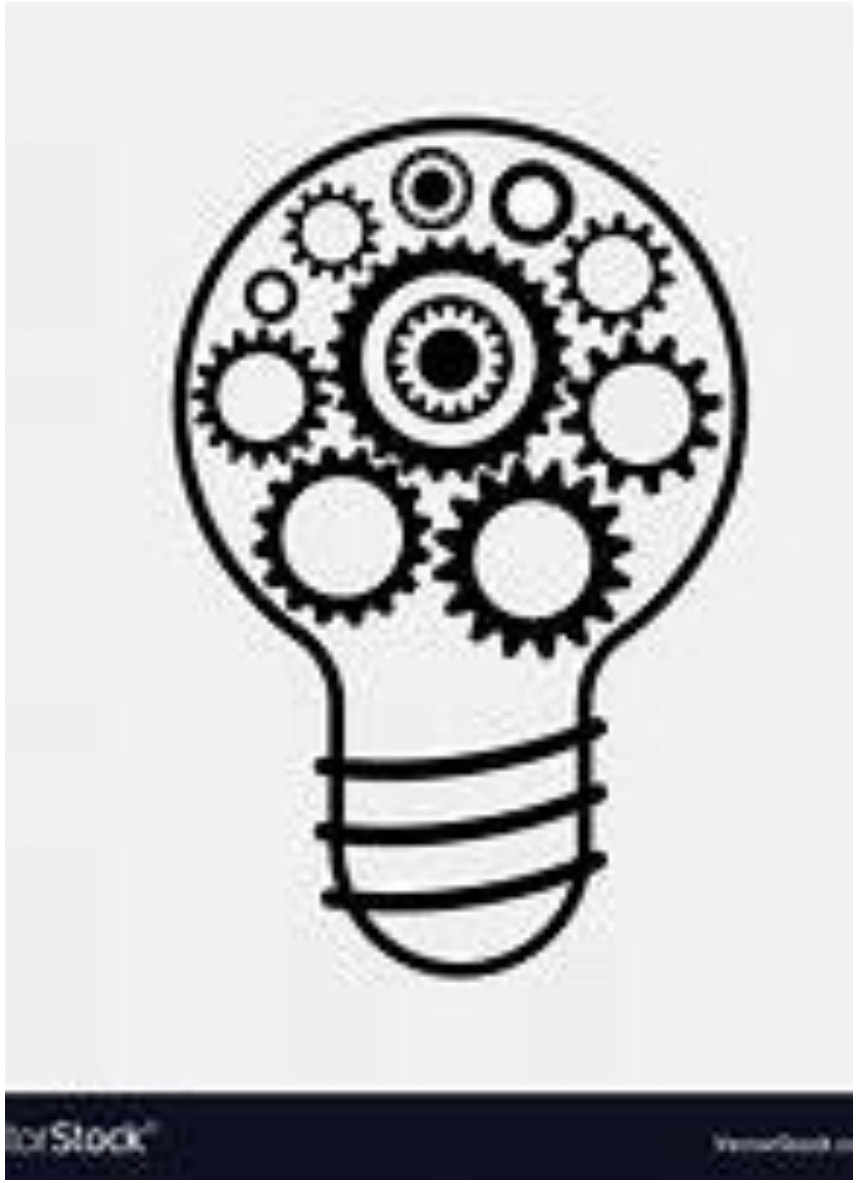

IDEIAS?????

https://www.timeanddate.com/time/map/

What time is it?
Have you heard about Greenwich?

- https://www.bing.com/videos/search?q=short+video+of+greenwich&docid=608013832740276137&mid=1DE2A633817D443AB4251DE2A633817D443AB425&view=detail&FORM=VIRE

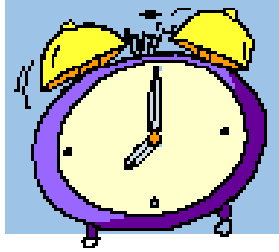

What time is it ?

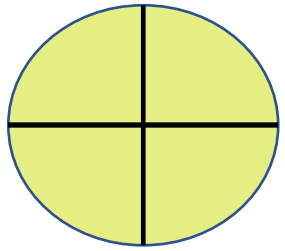

15 minutes

=

a quarter

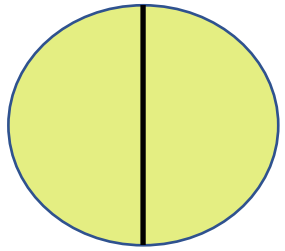

30 minutes

=

half

7:00

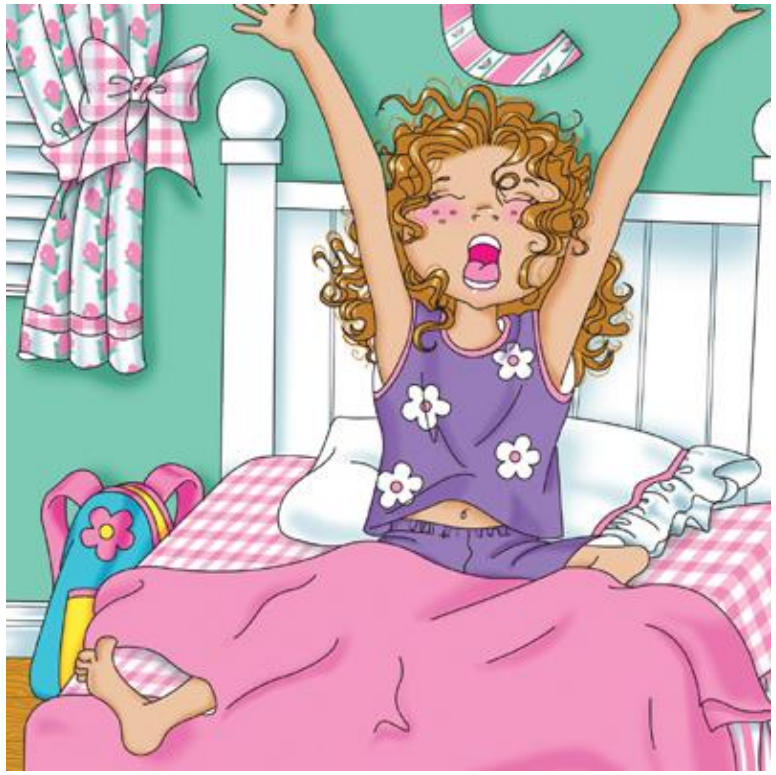

It’s seven **o’clock**.

7:10

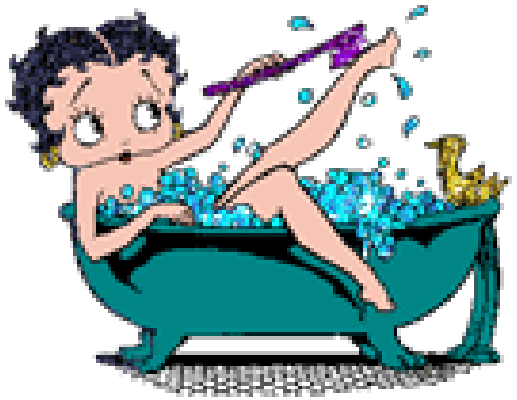

It’s ten
past seven.

7:20

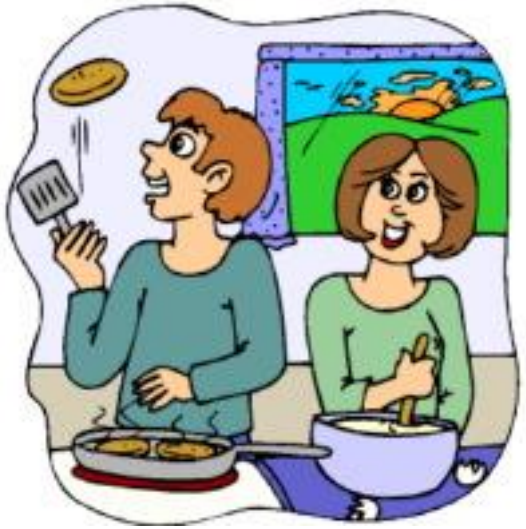

It’s twenty
past seven.

7:45

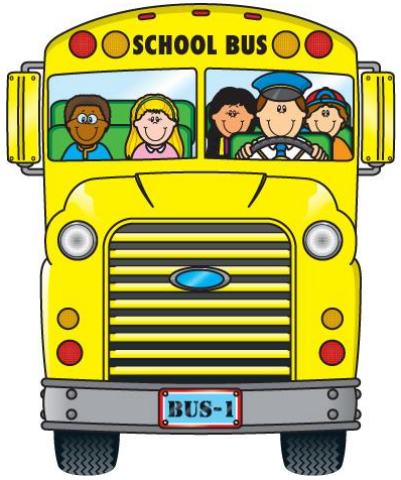

It’s a quarter
to eight.

8:00

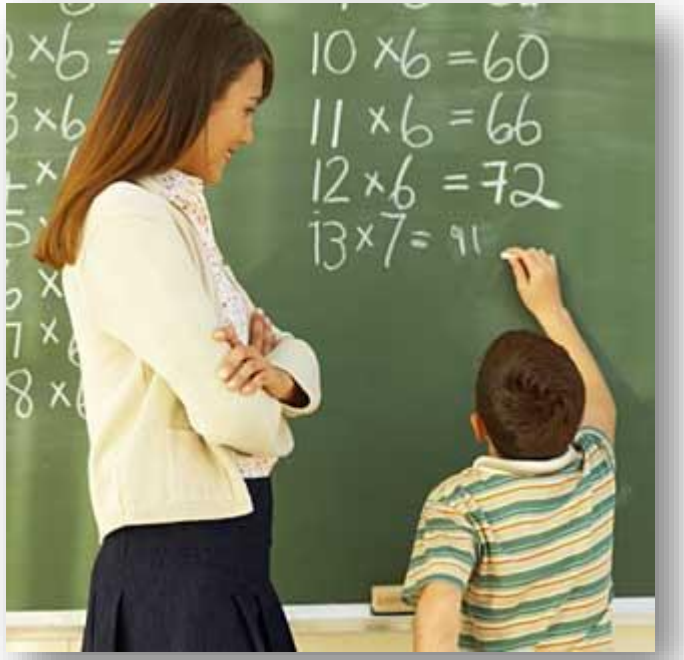

It’s eight **o’clock**.

12:30

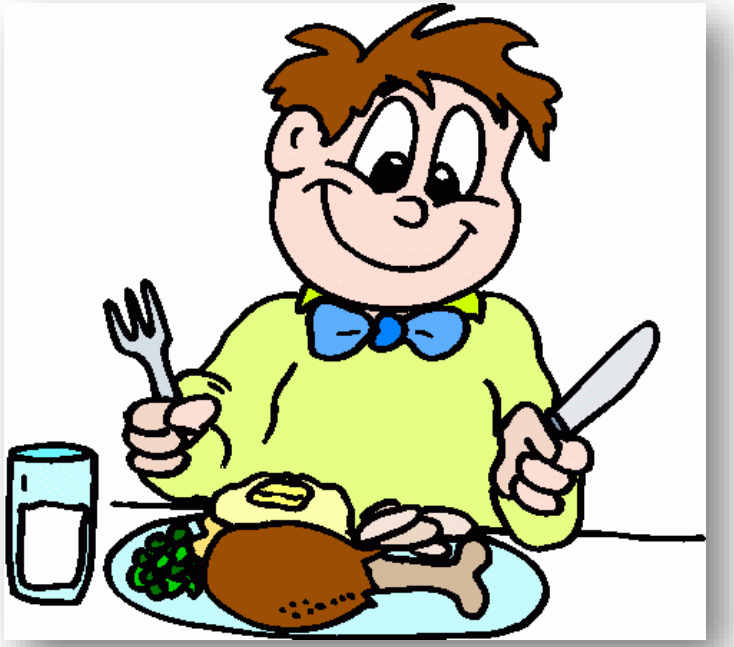

It’s half **past** twelve .

2:05

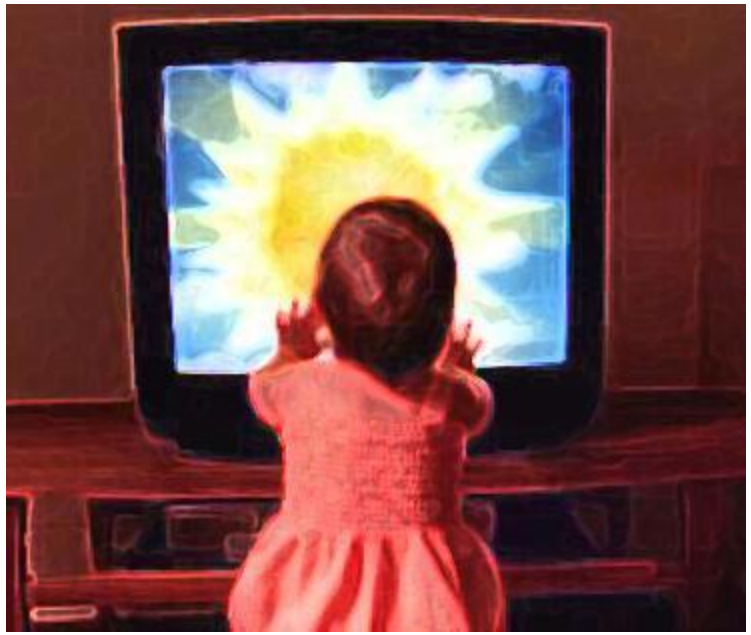

It’s five **past** two.

3:20

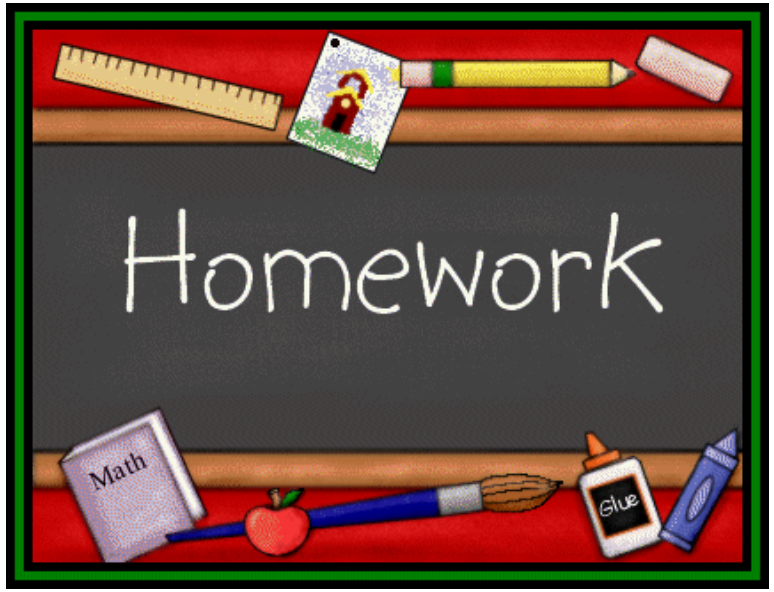

It’s twenty **past** three.

5:15

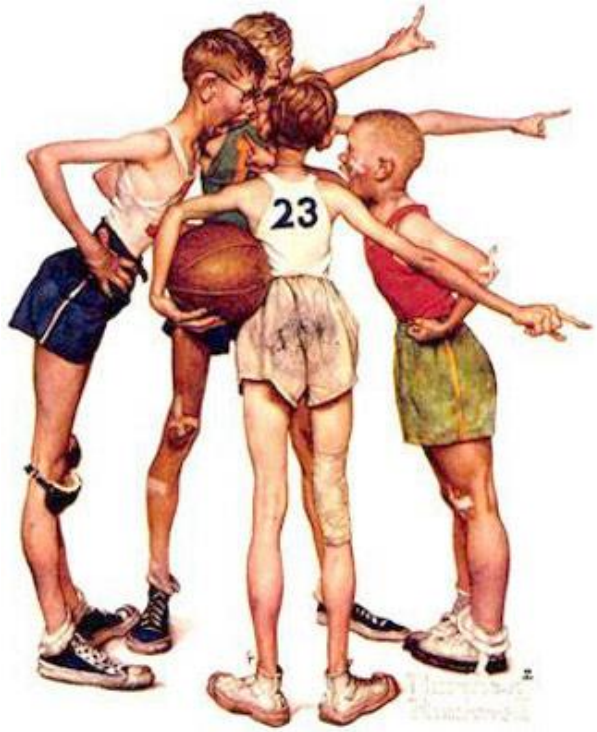

It’s a quarter **past** five.

6:45

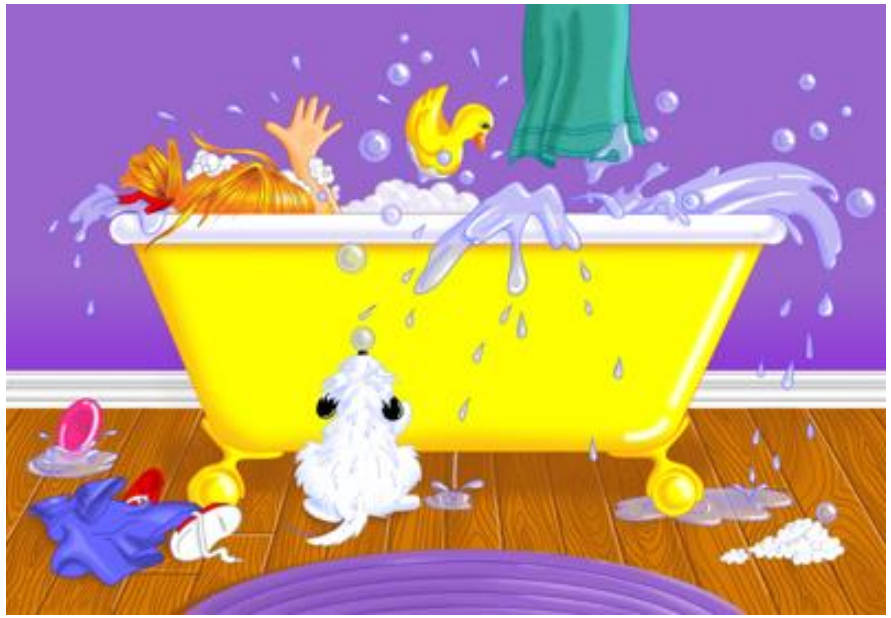

It’s a quarter **to** seven.

7:15

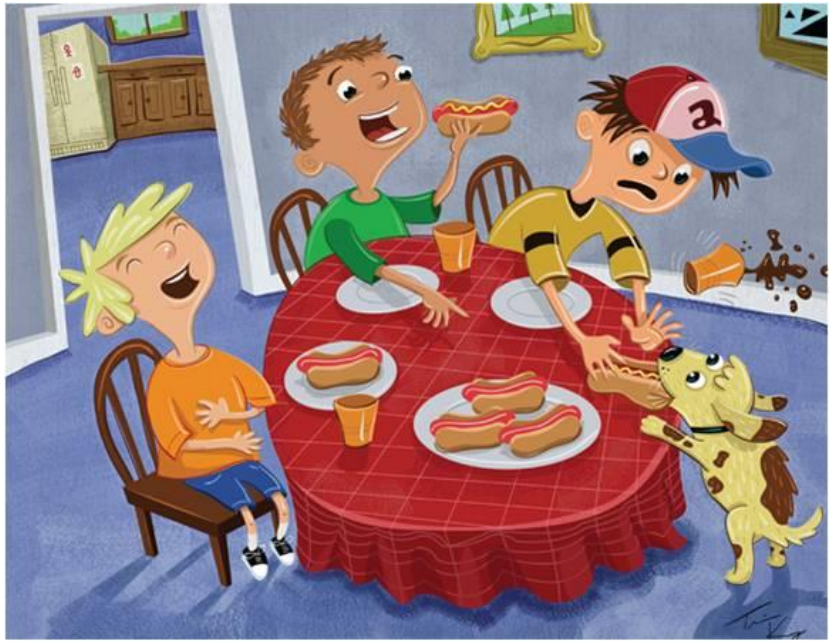

It’s a quarter **past** seven.

8:10

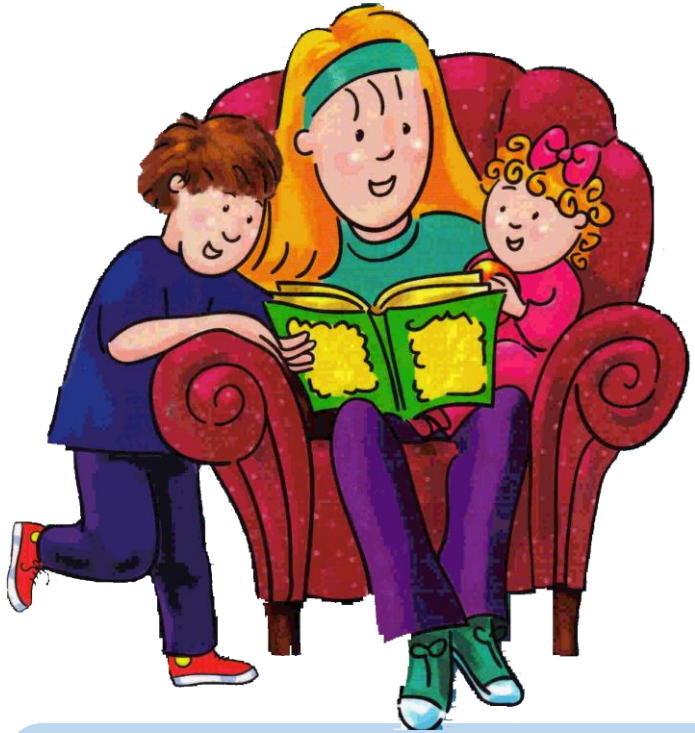

It’s ten **after** eight .

9:00

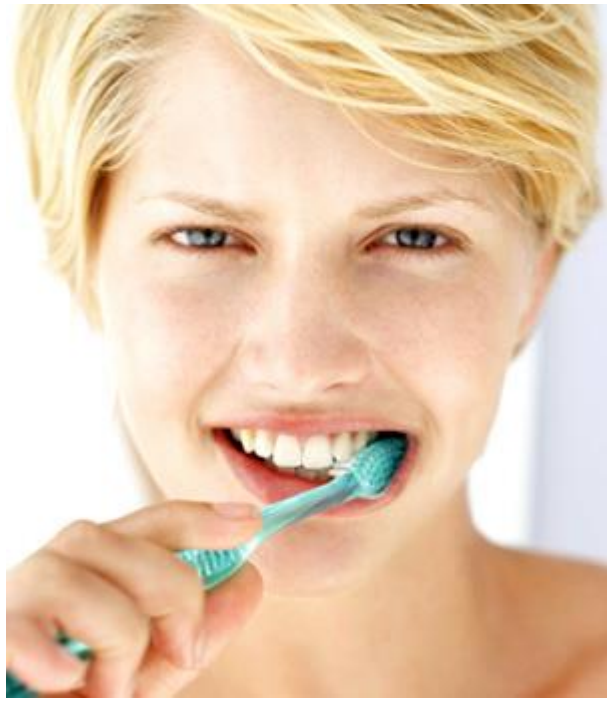

It’s nine **o’clock**.

9:20

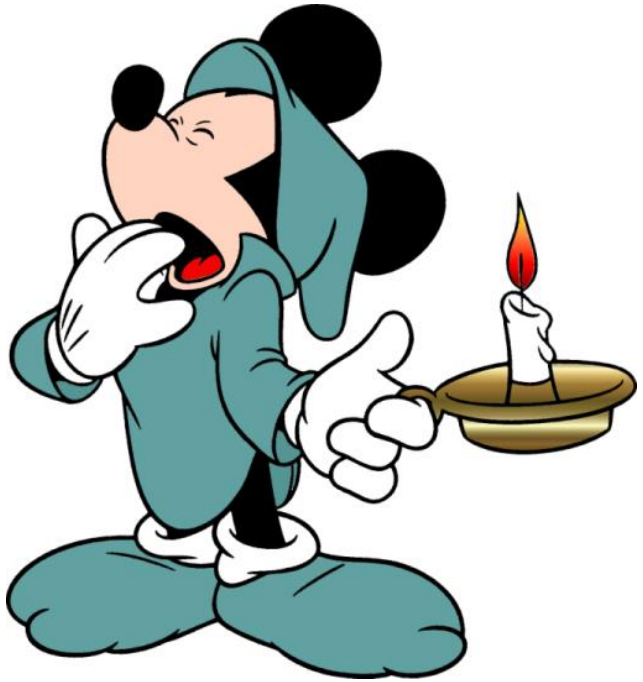

It’s twenty
after nine

What time is it?

7:00	It’s [redacted] o’clock.
7:10	It’s ten [redacted] seven.
7:20	It’s twenty after [redacted].
7:45	It’s a [redacted] to eight.

It’s your turn now!

- Connect to the link and do the exercises

- https://www.gamestolearnenglish.com/telling-the-time/

- https://agendaweb.org/exercises/vocabulary/time/time-1