SSC CGL Tier 2 Oct 26, 2023 Shift 1 Question Paper with Answers

Roll Number	
Candidate Name	
Venue Name	
Exam Date	26/10/2023
Exam Time	9:00 AM - 12:00 PM
Subject	CGLE 2023 Tier II Paper I

Section : **Mathematical Abilities**

Q.1 The average of 25, 46 and 'y' is 11. What is the value of 'y'?

Ans
✔ 1. –38
✘ 2. –34
✘ 3. –36
✘ 4. –37

Question ID : **264330171105**
Option 1 ID : **264330671036**
Option 2 ID : **264330671038**
Option 3 ID : **264330671037**
Option 4 ID : **264330671035**
Status : **Answered**
Chosen Option : **1**

Q.2 From the top of a tower, the angle of depression of the top of a 10 m high building is 60°. If the distance between the tower and the building is $50\sqrt{3}$ m, find the height of the tower.

Ans
✘ 1. 150 m
✘ 2. 100 m
✔ 3. 160 m
✘ 4. 140 m

Question ID : **264330172607**
Option 1 ID : **264330676981**
Option 2 ID : **264330676979**
Option 3 ID : **264330676982**
Option 4 ID : **264330676980**
Status : **Answered**
Chosen Option : **3**

Q.3 A merchant fixes the sale price of his goods at 42% above the cost price. He sells his goods at a 15% discount marked price. His percentage of profit (rounded off to the nearest integer) is:

Ans
✔ 1. 21%
✘ 2. 42%
✘ 3. 35%
✘ 4. 27%

Question ID : **264330166057**
Option 1 ID : **264330651304**
Option 2 ID : **264330651303**
Option 3 ID : **264330651306**
Option 4 ID : **264330651305**
Status : **Answered**
Chosen Option : **1**

Prepp
Your Personal Exams Guide

Q.4 **A set of data presented in the form of a frequency distribution table with class intervals and their respective frequencies had a mode of 48.5. The lower boundary of the modal class was 46.5; the frequency of the modal class was 34; the frequency of the class interval just preceding the modal class was 32 and the frequency of the class interval just succeeding the modal class was 25. What was the width of the modal class?**

Ans
✗ 1. 12
✗ 2. 10.5
✓ 3. 11
✗ 4. 10

Question ID : **264330171141**
Option 1 ID : **264330671182**
Option 2 ID : **264330671180**
Option 3 ID : **264330671181**
Option 4 ID : **264330671179**
Status : **Answered**
Chosen Option : **3**

Q.5 An equilateral triangle ABC surmounts a square BCDE. The value of $\angle EAB + 3\angle AEB$ is:

Ans
✓ 1. 60°
✗ 2. 80°
✗ 3. 280°
✗ 4. 240°

Question ID : **264330173723**
Option 1 ID : **264330681358**
Option 2 ID : **264330681357**
Option 3 ID : **264330681355**
Option 4 ID : **264330681356**
Status : **Not Answered**
Chosen Option : **--**

Q.6 **The marks obtained by 15 students out of a maximum of 25 in a test are given as 13, 11, 16, 15, 18, 12, 13, 14, 10, 22, 15, 21, 20, 17 and 24. Find the product of the modes of this set of data.**

Ans
✗ 1. 192
✗ 2. 210
✗ 3. 182
✓ 4. 195

Question ID : **264330171139**
Option 1 ID : **264330671171**
Option 2 ID : **264330671174**
Option 3 ID : **264330671172**
Option 4 ID : **264330671173**
Status : **Answered**
Chosen Option : **4**

Q.7 **Two friends A and B started a business by investing ₹1,50,000 and ₹2,50,000, respectively. They agreed to distribute their earnings in the same ratio of their investments. After an year, the profit earned was ₹6,00,000. Each of them added ₹50,000 to their respective profits and invested in a different project. If this project gave an yield of ₹4,20,000, then A's share in the profit is:**

Ans
✗ 1. ₹2,35,000
✓ 2. ₹1,65,000
✗ 3. ₹1,97,000
✗ 4. ₹1,84,000

Question ID : **264330171718**
Option 1 ID : **264330673475**
Option 2 ID : **264330673478**
Option 3 ID : **264330673476**
Option 4 ID : **264330673477**
Status : **Answered**
Chosen Option : **2**

Q.8 **The ratio of the length, width and height of a closed cuboid is given as 6 : 3 : 2. The total surface area of this cuboid is given as 1800 cm^2. Find the volume (in cm^3) of this cuboid.**

Ans
✗ 1. 4650
✗ 2. 4800
✓ 3. 4500
✗ 4. 4200

Question ID : **264330171151**
Option 1 ID : **264330671221**
Option 2 ID : **264330671222**
Option 3 ID : **264330671220**
Option 4 ID : **264330671219**
Status : **Answered**
Chosen Option : **3**

Q.9 **B purchased 15 kg apples at the rate of ₹180 per kg from a wholesaler who uses a weight of 950 grams for the kg weight. B sold all these apples at ₹180 per kg but used a weight of 750 grams for the kg weight. Find the percentage profit earned by B in the transaction (correct to 2 places of decimal).**

Ans
✗ 1. 22.55%
✗ 2. 25.75%
✗ 3. 33.33%
✓ 4. 26.67%

Question ID : **264330171866**
Option 1 ID : **264330674058**
Option 2 ID : **264330674057**
Option 3 ID : **264330674055**
Option 4 ID : **264330674056**
Status : **Not Answered**
Chosen Option : **--**

Prepp
Your Personal Exams Guide

Q.10 If $P(A \cup B) = \frac{5}{9}$, $P(\bar{A} \cup \bar{B}) = \frac{13}{27}$, $P(A) = \frac{11}{18}$, then the odds against the event B are:

Ans

✗ 1. $\frac{38}{17}$

✗ 2. $\frac{7}{57}$

✓ 3. $\frac{29}{25}$

✗ 4. $\frac{47}{7}$

Question ID : **264330172352**
Option 1 ID : **264330675959**
Option 2 ID : **264330675961**
Option 3 ID : **264330675962**
Option 4 ID : **264330675960**
Status : **Not Answered**
Chosen Option : **--**

Q.11 The average weight of the first thirteen persons among fourteen persons is 78 kg. The weight of the 14th person is 39 kg more than the average weight of all the fourteen persons. Find the weight of the 14th person.

Ans

✗ 1. 118 kg

✗ 2. 98 kg

✗ 3. 110 kg

✓ 4. 120 kg

Question ID : **264330164084**
Option 1 ID : **264330643589**
Option 2 ID : **264330643587**
Option 3 ID : **264330643588**
Option 4 ID : **264330643590**
Status : **Answered**
Chosen Option : **4**

Q.12 What is the single discount equivalent to the successive discounts of 20%, 35%, and 10%?

Ans

✓ 1. 53.2%

✗ 2. 65.4%

✗ 3. 48.7%

✗ 4. 42.3%

Question ID : **264330164051**
Option 1 ID : **264330643457**
Option 2 ID : **264330643455**
Option 3 ID : **264330643456**
Option 4 ID : **264330643458**
Status : **Answered**
Chosen Option : **1**

Prepp
Your Personal Exams Guide

Q.13 **Three cards are drawn one after another with replacement from a pack of cards. What is the probability of getting first card a Jack, second card a black card, and third card an even numbered card?**

Ans

✔ 1. $\frac{5}{338}$

✘ 2. $\frac{20}{338}$

✘ 3. $\frac{25}{26}$

✘ 4. $\frac{5}{169}$

Question ID : **264330172307**
Option 1 ID : **264330675787**
Option 2 ID : **264330675790**
Option 3 ID : **264330675789**
Option 4 ID : **264330675788**
Status : **Not Answered**
Chosen Option : **--**

Q.14 **At a certain time in a park, the number of heads and the number of legs of monkeys and human visitors were counted, and it was found that there were 54 heads and 148 legs. Find the number of monkeys in the park.**

Ans

✔ 1. 20

✘ 2. 16

✘ 3. 18

✘ 4. 14

Question ID : **264330164103**
Option 1 ID : **264330643666**
Option 2 ID : **264330643664**
Option 3 ID : **264330643665**
Option 4 ID : **264330643663**
Status : **Answered**
Chosen Option : **1**

Q.15 **Vipin travels one-third of the distance of a journey at a speed of 30 km/h and the remaining distance at a speed of 40 km/h. If he took a total of 12 hours to complete the journey, what was the total distance (in km) of the journey?**

Ans

✔ 1. 432

✘ 2. 450

✘ 3. 445

✘ 4. 412

Question ID : **264330171869**
Option 1 ID : **264330674069**
Option 2 ID : **264330674067**
Option 3 ID : **264330674068**
Option 4 ID : **264330674070**
Status : **Answered**
Chosen Option : **1**

Prepp
Your Personal Exams Guide

Q.16 **80 litres of a mixture of spirit and water in the ratio 7 : 9 is present in a container A. 20 litres of the mixture is transferred to another container B. Then the container A is filled with 20 litres of water. Then 32 litres of the mixture is again transferred to container B. The ratio of water to spirit of the mixture in container B is equal to:**

Ans
✗ 1. 41 : 87
✗ 2. 87 : 41
✓ 3. 131 : 77
✗ 4. 77 : 131

Question ID : **264330172343**
Option 1 ID : **264330675924**
Option 2 ID : **264330675923**
Option 3 ID : **264330675926**
Option 4 ID : **264330675925**
Status : **Not Answered**
Chosen Option : **--**

Q.17 **A solid cube, whose each edge is of length 48 cm, is melted. Identical solid cubes, each of volume 64 cm^3, are made out of this molten cube, without any wastage. How many such small cubes are obtained?**

Ans
✓ 1. 1728
✗ 2. 1718
✗ 3. 1748
✗ 4. 1738

Question ID : **264330171148**
Option 1 ID : **264330671210**
Option 2 ID : **264330671207**
Option 3 ID : **264330671208**
Option 4 ID : **264330671209**
Status : **Answered**
Chosen Option : **1**

Q.18
What is the value of $\left[\frac{1}{8}+\left\{\frac{1}{6}\times\left(\frac{36}{45}\div\frac{24}{25}\right)-\left(\frac{12}{21}\times\frac{14}{15}\div\frac{24}{45}\right)\right\}+\frac{27}{36}\right]$?

Ans
✗ 1. $\frac{1}{36}$
✓ 2. $\frac{1}{72}$
✗ 3. $\frac{1}{108}$
✗ 4. $\frac{1}{27}$

Question ID : **264330172610**
Option 1 ID : **264330676992**
Option 2 ID : **264330676991**
Option 3 ID : **264330676994**
Option 4 ID : **264330676993**
Status : **Not Answered**
Chosen Option : **--**

Q.19 Two pillars of equal height stand on either side of a roadway which is 150 m wide. At a point in the road between pillars, the elevations of the pillars are x° and y° so that $tanx^{\circ} = \frac{2}{5}, tany^{\circ} = \frac{3}{5}$, then the height of each pillar is:

Ans
1. 39 m
2. 36 m
3. 42 m
4. 33 m

Question ID : **264330171729**
Option 1 ID : **264330673521**
Option 2 ID : **264330673519**
Option 3 ID : **264330673522**
Option 4 ID : **264330673520**
Status : **Not Answered**
Chosen Option : **--**

Q.20 The cost of 2 pencils and 3 pens is ₹55 and the cost of 7 pencils and 2 pens is ₹65. What is the total price (in ₹) of one pen and one pencil?

Ans
1. 15
2. 25
3. 12
4. 20

Question ID : **264330163904**
Option 1 ID : **264330642869**
Option 2 ID : **264330642868**
Option 3 ID : **264330642870**
Option 4 ID : **264330642867**
Status : **Answered**
Chosen Option : **4**

Q.21 If P : Q = 3 : 4 and Q : R = 4 : 7, then find the value of (P + Q) : (Q + R) : (R + P).

Ans
1. 11 : 4 : 7
2. 10 : 3 : 11
3. 3 : 4 : 7
4. 7 : 11 : 10

Question ID : **264330164089**
Option 1 ID : **264330643609**
Option 2 ID : **264330643610**
Option 3 ID : **264330643607**
Option 4 ID : **264330643608**
Status : **Answered**
Chosen Option : **4**

Prepp
Your Personal Exams Guide

Q.22 A six-digit number 11p9q4 is divisible by 24. Then the greatest possible value for pq is:

Ans
✔ 1. 56
✘ 2. 68
✘ 3. 42
✘ 4. 32

Question ID : **264330172341**
Option 1 ID : **264330675916**
Option 2 ID : **264330675918**
Option 3 ID : **264330675917**
Option 4 ID : **264330675915**
Status : **Answered**
Chosen Option : **1**

Q.23 The compound interest on ₹10,000 at 20% per annum is ₹4,641. If the compounding is done half-yearly, then for how many years was the sum invested?

Ans
✘ 1. 4
✘ 2. 6
✘ 3. 3
✔ 4. 2

Question ID : **264330163897**
Option 1 ID : **264330642840**
Option 2 ID : **264330642842**
Option 3 ID : **264330642841**
Option 4 ID : **264330642839**
Status : **Answered**
Chosen Option : **4**

Q.24 Hari, Kamal and Lalit contested an election in which 6050 votes were polled and none of the votes were invalid. Kamal got 42% more votes than the total votes obtained by Hari and Lalit together. If Lalit obtained only 8% of the total polled votes, find the number of votes obtained by Hari.

Ans
✔ 1. 2016
✘ 2. 1668
✘ 3. 1912
✘ 4. 1556

Question ID : **264330171864**
Option 1 ID : **264330674050**
Option 2 ID : **264330674048**
Option 3 ID : **264330674049**
Option 4 ID : **264330674047**
Status : **Not Answered**
Chosen Option : **--**

Prepp
Your Personal Exams Guide

Q.25 A and B can complete a job together in 12.5 days; B and C can complete the same job together in 18.75 days, while C and A can complete the same job together in 15 days. In how many days will A, B and C together be able to complete the same job alongside D, who is only 40% as efficient as C?

Ans

✗ 1. $9\frac{1}{3}$

✗ 2. $9\frac{2}{3}$

✓ 3. $9\frac{7}{27}$

✗ 4. $9\frac{17}{27}$

Question ID : **264330171134**
Option 1 ID : **264330671154**
Option 2 ID : **264330671151**
Option 3 ID : **264330671153**
Option 4 ID : **264330671152**
Status : **Not Answered**
Chosen Option : **--**

Q.26 The average age of A, B and C is 20 years. Two years ago the sum of the ages of A and B was 6 more than that of C. Find the present age of C.

Ans

✗ 1. 25 years

✗ 2. 29 years

✗ 3. 28 years

✓ 4. 26 years

Question ID : **264330171874**
Option 1 ID : **264330674087**
Option 2 ID : **264330674090**
Option 3 ID : **264330674089**
Option 4 ID : **264330674088**
Status : **Answered**
Chosen Option : **4**

Q.27 Find the value of

$$\frac{\sqrt{1.24} \times \sqrt{2.79}}{\sqrt{2.64} \times \sqrt{5.94}}$$

Ans

✓ 1. $\frac{31}{66}$

✗ 2. $\frac{31}{44}$

✗ 3. $\frac{33}{64}$

✗ 4. $\frac{33}{31}$

Question ID : **264330172972**
Option 1 ID : **264330678401**
Option 2 ID : **264330678400**
Option 3 ID : **264330678402**
Option 4 ID : **264330678399**
Status : **Answered**
Chosen Option : **1**

Prepp
Your Personal Exams Guide

Q.28 If $A = \frac{58^2-25^2}{46^2-37^2}$, $B = \frac{26^2-15^2}{56^2-15^2}$, then the value of $\frac{1}{B} - \frac{20}{A}$ is:

Ans
✗ 1. 2
✓ 2. 1
✗ 3. −1
✗ 4. 0

Question ID : **264330171945**
Option 1 ID : **264330674362**
Option 2 ID : **264330674361**
Option 3 ID : **264330674359**
Option 4 ID : **264330674360**
Status : **Not Answered**
Chosen Option : **--**

Q.29 The simple interest earned on ₹2,800 at a rate of 10% per annum for 3 years is ₹x and ₹1,736 is the simple interest earned on ₹6,200 at a rate of 14% for y years, then the value of x/y is:

Ans
✗ 1. 140
✗ 2. 380
✗ 3. 550
✓ 4. 420

Question ID : **264330171719**
Option 1 ID : **264330673480**
Option 2 ID : **264330673482**
Option 3 ID : **264330673479**
Option 4 ID : **264330673481**
Status : **Answered**
Chosen Option : **4**

Q.30 One chord of a circle is given as 20.5 cm. Then the radius (r) of the circle must be:

Ans
✗ 1. r = 10cm
✗ 2. r < 10.25
✗ 3. r > 10.25
✓ 4. r ≥ 10.25

Question ID : **264330172602**
Option 1 ID : **264330676961**
Option 2 ID : **264330676959**
Option 3 ID : **264330676960**
Option 4 ID : **264330676962**
Status : **Not Answered**
Chosen Option : **--**

Section : **Reasoning and General Intelligence**

Prepp
Your Personal Exams Guide

Q.1 **A statement is followed by four conclusions. Which of the conclusions is/are true based on the given statement?**
Statement:
I < M < F ≤ D ≤ S = J
Conclusions:
I) S < M
II) F = S
III) I > J
IV) M < D

Ans
✔ 1. Only conclusion IV is true.
✘ 2. Conclusions I and III are true.
✘ 3. Only conclusion II is true.
✘ 4. Conclusions IV and II are true.

Question ID : **264330171840**
Option 1 ID : **264330673951**
Option 2 ID : **264330673954**
Option 3 ID : **264330673952**
Option 4 ID : **264330673953**
Status : **Answered**
Chosen Option : **1**

Q.2 **Given below is a statement followed by two possible reasons numbered I and II. Read the statement carefully and decide which of the two explain(s) the event/observation/information given in the statement.**
statement:
In India, large cities have attracted migrant population from across rural parts of the country. According to 2011 census, in India's six largest metros (Delhi, Mumbai, Chennai, Bengaluru, Kolkata and Hyderabad), approximately 48% of the residents were migrants.
reasons:
I) Migration happens due to availability of better career and economic prospects in cities.
II) Migration happens because people like travelling and exploring new cities.

Ans
✔ 1. Only I is a possible reason.
✘ 2. Neither I nor II is a possible reason.
✘ 3. Both I and II are possible reasons.
✘ 4. Only II is a possible reason.

Question ID : **264330163769**
Option 1 ID : **264330642327**
Option 2 ID : **264330642329**
Option 3 ID : **264330642330**
Option 4 ID : **264330642328**
Status : **Answered**
Chosen Option : **1**

Q.3 **What should come in place of the question mark (?) in the given series?**
18, 74, 298, 1194, 4778, ?

Ans
✘ 1. 19116
✘ 2. 19112
✔ 3. 19114
✘ 4. 19110

Question ID : **264330171936**
Option 1 ID : **264330674330**
Option 2 ID : **264330674328**
Option 3 ID : **264330674329**
Option 4 ID : **264330674327**
Status : **Answered**
Chosen Option : **3**

Q.4

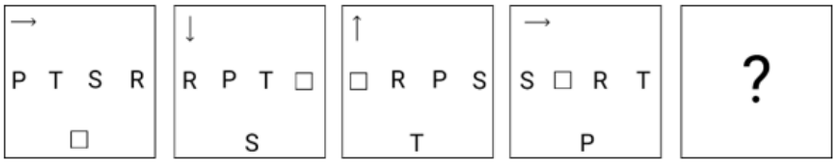

Identify the figure given in the options which when put in place of (?) will logically complete the series.

Ans

✔ 1.
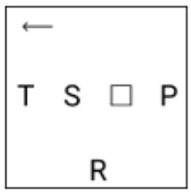

✘ 2.
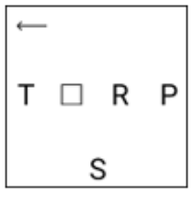

✘ 3.
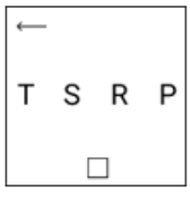

✘ 4.
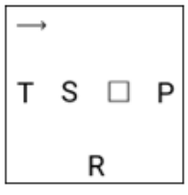

Question ID : **264330162980**
Option 1 ID : **264330639235**
Option 2 ID : **264330639237**
Option 3 ID : **264330639236**
Option 4 ID : **264330639238**
Status : **Not Answered**
Chosen Option : **--**

Q.5 **What approximate value will come in place of the question mark (?) in the following equation?**
49.85 – 5.31 + 9.97 = ?

Ans
✘ 1. 19
✘ 2. 37
✘ 3. 6
✔ 4. 55

Question ID : **264330170892**
Option 1 ID : **264330670196**
Option 2 ID : **264330670197**
Option 3 ID : **264330670195**
Option 4 ID : **264330670198**
Status : **Answered**
Chosen Option : **4**

Prepp
Your Personal Exams Guide

Q.6 **Select the set in which the numbers are related in the same way as are the numbers of the following sets.**
(NOTE: Operations should be performed on the whole numbers, without breaking down the numbers into its constituent digits. E.g., 13 – Operations on 13 such as adding /subtracting /multiplying etc. to 13 can be performed. Breaking down 13 into 1 and 3 and then performing mathematical operations on 1 and 3 is not allowed.)
(5, 5, 25)
(2, 5, 10)

Ans
✔ 1. (3, 3, 9)
✘ 2. (4, 4, 20)
✘ 3. (7, 3, 14)
✘ 4. (9, 3, 26)

Question ID : **264330170859**
Option 1 ID : **264330670063**
Option 2 ID : **264330670064**
Option 3 ID : **264330670065**
Option 4 ID : **264330670066**
Status : **Answered**
Chosen Option : **1**

Q.7 **Select the correct option that indicates the arrangement of the given words in a logical and meaningful order.**

1. Shirt piece
2.Thread
3. Fabric
4. Shirt
5. Cotton

Ans
✔ 1. 5, 2, 3, 1, 4
✘ 2. 3, 5, 1, 2, 4
✘ 3. 5, 3, 1, 2, 4
✘ 4. 3, 1, 2, 4, 5

Question ID : **264330166334**
Option 1 ID : **264330652396**
Option 2 ID : **264330652395**
Option 3 ID : **264330652398**
Option 4 ID : **264330652397**
Status : **Answered**
Chosen Option : **1**

Q.8 **Select the combination of letters that when sequentially placed in the blanks of the given series will complete the series.**
A_DF GI_L MOP_ _UVX YA_D

Ans
✘ 1. BJQRB
✔ 2. CJRSB
✘ 3. BJRSB
✘ 4. CJQRB

Question ID : **264330163998**
Option 1 ID : **264330643243**
Option 2 ID : **264330643244**
Option 3 ID : **264330643246**
Option 4 ID : **264330643245**
Status : **Answered**
Chosen Option : **2**

Prepp
Your Personal Exams Guide

Q.9 **Each of the digits in the number 7148356 is arranged in ascending order from left to right. The position of how many digits will remain unchanged as compared to that in the original number?**

Ans
✗ 1. None
✓ 2. One
✗ 3. Two
✗ 4. Three

Question ID : **264330170901**
Option 1 ID : **264330670231**
Option 2 ID : **264330670232**
Option 3 ID : **264330670233**
Option 4 ID : **264330670234**
Status : **Answered**
Chosen Option : **2**

Q.10 **What will come in the place of the question mark (?) in the following equation if '+' and '–' are interchanged and '×'and '÷' are interchanged?**
163 ÷ 3 + 147 × 7 – 1 = ?

Ans
✗ 1. 489
✗ 2. 459
✗ 3. 479
✓ 4. 469

Question ID : **264330170917**
Option 1 ID : **264330670298**
Option 2 ID : **264330670295**
Option 3 ID : **264330670297**
Option 4 ID : **264330670296**
Status : **Answered**
Chosen Option : **4**

Q.11 **A certain number of people are sitting in a row, facing north. N is sitting third to the left of P. M is sitting third to the left of N. O is sitting third to the left of M. M is sitting between O and N. N is sitting between M and P. If no other person is sitting in the row, what is the total number of persons seated?**

Ans
✗ 1. 9
✓ 2. 10
✗ 3. 8
✗ 4. 11

Question ID : **264330171855**
Option 1 ID : **264330674012**
Option 2 ID : **264330674011**
Option 3 ID : **264330674013**
Option 4 ID : **264330674014**
Status : **Answered**
Chosen Option : **2**

Prepp
Your Personal Exams Guide

Q.12 **Three of the following word pairs are alike in some manner and hence form a group. Which word pair does not belong to that group? (The words must be considered as meaningful English words and must not be grouped based on the number of letters/number of consonants/vowels in the word.)**

Ans
✗ 1. Travel : Tour
✓ 2. Close : Distant
✗ 3. Look : See
✗ 4. Carry : Lift

Question ID : **264330171845**
Option 1 ID : **264330673973**
Option 2 ID : **264330673972**
Option 3 ID : **264330673974**
Option 4 ID : **264330673971**
Status : **Answered**
Chosen Option : **2**

Q.13 **What will come in the place of the question mark (?) in the following equation if '+' and '–' are interchanged and '×'and '÷' are interchanged?**
113 ÷ 4 – 217 × 7 + 4 = ?

Ans
✗ 1. 467
✗ 2. 459
✗ 3. 477
✓ 4. 479

Question ID : **264330170921**
Option 1 ID : **264330670312**
Option 2 ID : **264330670311**
Option 3 ID : **264330670313**
Option 4 ID : **264330670314**
Status : **Answered**
Chosen Option : **4**

Q.14 **A question is given, followed by two statements labelled I and II. Identify which of the statements is/are sufficient to answer the question.**
Question:
A, B, C, D, E and F are sitting around a circular table. Each of them faces either the centre of the table or outside (i.e., opposite to the centre). In which direction is D facing?
Statements:
(I) B sits second to the right of F and both are facing the centre. Only two people are sitting between A and E from the either sides. Both A and E are facing the same direction. A is not an immediate neighbor of B.
(II) C is facing the opposite direction of B. D is sitting to the second left of C.

Ans
✗ 1. Statement I alone is sufficient to answer the question while statement II is not.
✓ 2. Statements I and II together are not sufficient to answer the question.
✗ 3. Statement II alone is sufficient to answer the question while statement I is not.
✗ 4. Statements I and II together are sufficient to answer the question.

Question ID : **264330173697**
Option 1 ID : **264330681255**
Option 2 ID : **264330681258**
Option 3 ID : **264330681256**
Option 4 ID : **264330681257**
Status : **Marked For Review**
Chosen Option : **2**

Prepp
Your Personal Exams Guide

Q.15

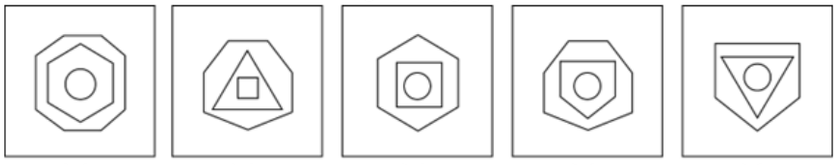

Four of the following five figures are alike in a certain way and thus form a group. Which is the one that does NOT belong to that group?

(A) (B) (C) (D) (E)

Ans
✗ 1. C
✗ 2. D
✓ 3. B
✗ 4. A

Question ID : **264330162869**
Option 1 ID : **264330638793**
Option 2 ID : **264330638794**
Option 3 ID : **264330638792**
Option 4 ID : **264330638791**
Status : **Answered**
Chosen Option : **3**

Q.16 **One statement is given, and it is followed by two inferences numbered I and II. Read the statement and decide which of the inferences is/are true for the given statement.**
Statements: Fuel prices in India are inflating day by day, and there is no upper limit in its price increase.
Inferences:
I. Central and State governments have not cut down their respective taxes on fuel.
II. Inflation in the international market is influencing the rising fuel prices.

Ans
✗ 1. Both inferences I and II are true.
✗ 2. Only inference II is true.
✓ 3. Neither inference I nor II is true.
✗ 4. Only inference I is true.

Question ID : **264330171862**
Option 1 ID : **264330674042**
Option 2 ID : **264330674040**
Option 3 ID : **264330674041**
Option 4 ID : **264330674039**
Status : **Marked For Review**
Chosen Option : **1**

Q.17 **In this question, a question is followed by two statements numbered (I) and (II). You have to decide whether the data provided in the statements are sufficient to answer the question. Read both the statements and decide the appropriate answer.**
Question: How is Kishore related to Sujata?
(I) Navya is the daughter of Kishore. Vinita is the wife of Kishore.
(II) Aman is the brother of Navya. Sujata is the only daughter of Aman.

Ans
✗ 1. (II) alone is sufficient while (I) alone is not sufficient.
✗ 2. (I) alone is sufficient while (II) alone is not sufficient.
✓ 3. Both (I) and (II) together are needed.
✗ 4. Either (I) alone or (II) alone is sufficient.

Question ID : **264330173707**
Option 1 ID : **264330681296**
Option 2 ID : **264330681295**
Option 3 ID : **264330681298**
Option 4 ID : **264330681297**
Status : **Answered**
Chosen Option : **3**

Prepp
Your Personal Exams Guide

Q.18 **Select the option that is related to the third word in the same way as the second word is related to the first word.**
(The words must be considered as meaningful English words and must not be related to each other based on the number of letters/number of consonants/vowels in the word.)
Crowd : Dense : : Slope : ?

Ans
✗ 1. Plain
✗ 2. Tight
✗ 3. Fill
✓ 4. Steep

Question ID : **264330171853**
Option 1 ID : **264330674004**
Option 2 ID : **264330674003**
Option 3 ID : **264330674006**
Option 4 ID : **264330674005**
Status : **Marked For Review**
Chosen Option : **4**

Q.19 **What will come in the place of the question mark (?) in the following equation if '+' and '–' are interchanged and '×'and '÷' are interchanged?**
161 ÷ 4 + 75 × 5 – 4 = ?

Ans
✗ 1. 533
✓ 2. 633
✗ 3. 643
✗ 4. 543

Question ID : **264330170916**
Option 1 ID : **264330670294**
Option 2 ID : **264330670291**
Option 3 ID : **264330670292**
Option 4 ID : **264330670293**
Status : **Answered**
Chosen Option : **2**

Q.20 **Q is the mother of R. P is the husband of Q. S is the brother of R. How is P related to S?**

Ans
✓ 1. Father
✗ 2. Brother
✗ 3. Son
✗ 4. Wife's brother

Question ID : **264330172006**
Option 1 ID : **264330674599**
Option 2 ID : **264330674600**
Option 3 ID : **264330674601**
Option 4 ID : **264330674602**
Status : **Answered**
Chosen Option : **1**

Prepp
Your Personal Exams Guide

Q.21 **Seven people, A, B, C, D, E, F and G are sitting in a straight line, facing north. Only three people sit to the left of D. Only two people sit between D and A. B sits fifth to the right of C. G sits to the immediate right of E but somewhere to the left of A. Who sits to the extreme right?**

Ans
✗ 1. B
✓ 2. A
✗ 3. E
✗ 4. G

Question ID : **264330172003**
Option 1 ID : **264330674587**
Option 2 ID : **264330674590**
Option 3 ID : **264330674588**
Option 4 ID : **264330674589**
Status : **Answered**
Chosen Option : **2**

Q.22 **Select the combination of letters that when sequentially placed in the blanks of the given series will make it logically complete.**

P R _ Y _ _ R A _ Z P _ A _ Z

Ans
✗ 1. AZYZRY
✗ 2. APYZZY
✓ 3. AZPYRY
✗ 4. APYZRY

Question ID : **264330166307**
Option 1 ID : **264330652290**
Option 2 ID : **264330652289**
Option 3 ID : **264330652287**
Option 4 ID : **264330652288**
Status : **Answered**
Chosen Option : **3**

Prepp
Your Personal Exam Guide

Q.23

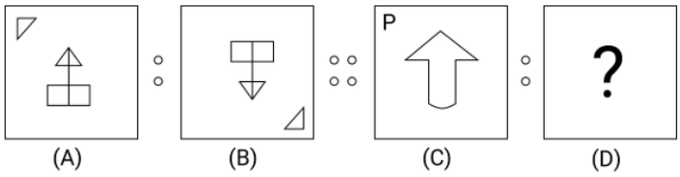

Figure A is related to B in a certain pattern. Following the same pattern, figure C is related to D. Study the pattern and select the figure which should be placed in place of D.

Ans

✗ 1.
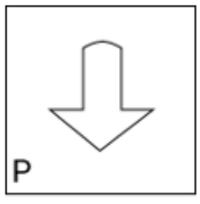

✗ 2.
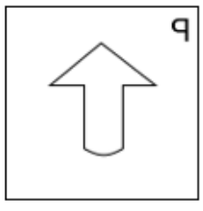

✓ 3.
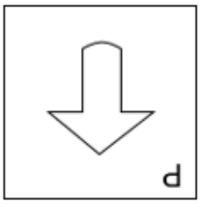

✗ 4.
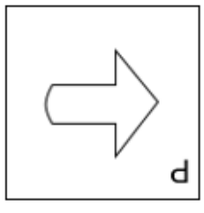

Question ID : **264330172907**
Option 1 ID : **264330678153**
Option 2 ID : **264330678152**
Option 3 ID : **264330678154**
Option 4 ID : **264330678151**
Status : **Answered**
Chosen Option : **3**

Q.24 How many meaningful English words can be formed with the second, fourth, fifth, and sixth letters of the word HOCKEY (when counted from left to right) using each letter only once in each word?

Ans

✗ 1. Three

✗ 2. Two

✗ 3. Zero

✓ 4. One

Question ID : **264330171997**
Option 1 ID : **264330674566**
Option 2 ID : **264330674565**
Option 3 ID : **264330674563**
Option 4 ID : **264330674564**
Status : **Not Answered**
Chosen Option : **--**

Prepp
Your Personal Exams Guide

Q.25 **Three of the following four number-pairs are alike in a certain way and thus form a group. Which is the pair that does not belong to that group?**
(NOTE : Operations should be performed on the whole numbers, without breaking down the numbers into its constituent digits. E.g. 13 – Operations on 13 such as adding /subtracting /multiplying etc. to 13 can be performed. Breaking down 13 into 1 and 3 and then performing mathematical operations on 1and 3 is not allowed.)

Ans
✗ 1. 13-117
✓ 2. 11-89
✗ 3. 18-162
✗ 4. 15-135

Question ID : **264330170879**
Option 1 ID : **264330670144**
Option 2 ID : **264330670143**
Option 3 ID : **264330670146**
Option 4 ID : **264330670145**
Status : **Answered**
Chosen Option : **2**

Q.26 **In a certain code language, 'BUTTER' is coded as 'CWWSCO' and 'THEORY' is coded as 'UJHNPV'. How will 'LATENT' be coded in that language?**

Ans
✗ 1. MDXCLQ
✓ 2. MCWDLQ
✗ 3. MEVCKR
✗ 4. MCWDMP

Question ID : **264330171860**
Option 1 ID : **264330674034**
Option 2 ID : **264330674031**
Option 3 ID : **264330674032**
Option 4 ID : **264330674033**
Status : **Answered**
Chosen Option : **2**

Q.27 **Read the given statements and conclusions carefully. You have to take the given statements to be true even if they seem to be at variance from commonly known facts. You have to decide which conclusions logically follow(s) from the given statements.**

Statements:
Some pens are books.
All book are cars.
Some cars are spoons.

Conclusions:
(I) : Some spoons are pens.
(II) : Some books are pens.

Ans
✗ 1. Only conclusion (I) follows
✓ 2. Only conclusion (II) follows
✗ 3. Both conclusions (I) and (II) follow
✗ 4. Neither conclusion (I) nor (II) follows

Question ID : **264330166327**
Option 1 ID : **264330652367**
Option 2 ID : **264330652368**
Option 3 ID : **264330652370**
Option 4 ID : **264330652369**
Status : **Answered**
Chosen Option : **2**

Q.28

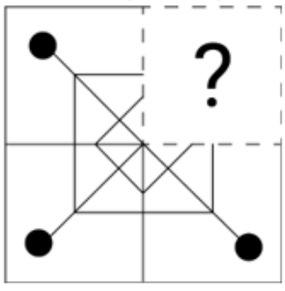

Select the option figure that will replace the question mark (?) in the figure given below to complete the pattern.

Ans

✗ 1. 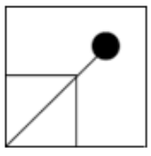

✓ 2. 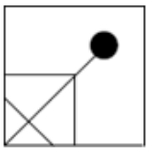

✗ 3. 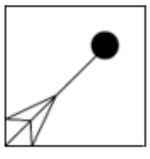

✗ 4. 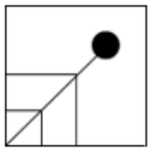

Question ID : **264330162946**
Option 1 ID : **264330639099**
Option 2 ID : **264330639101**
Option 3 ID : **264330639102**
Option 4 ID : **264330639100**
Status : **Answered**
Chosen Option : **2**

Q.29 **In a certain code language, 'CARD' is coded as '7359', 'SERV' is coded as '1256'and 'PACK' is coded as '8497'. What is the code for 'D' in the given code language?**

Ans

✗ 1. 9

✗ 2. 5

✗ 3. 7

✓ 4. 3

Question ID : **264330167811**
Option 1 ID : **264330658196**
Option 2 ID : **264330658198**
Option 3 ID : **264330658197**
Option 4 ID : **264330658195**
Status : **Answered**
Chosen Option : **4**

Q.30

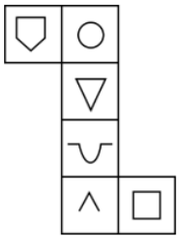

When the below given diagram is folded in the shape of a cube which symbol will face opposite to '^'?

Ans

✗ 1. 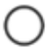

✗ 2. 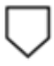

✓ 3. 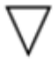

✗ 4. 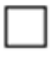

Question ID : **264330172905**
Option 1 ID : **264330678144**
Option 2 ID : **264330678143**
Option 3 ID : **264330678145**
Option 4 ID : **264330678146**
Status : **Answered**
Chosen Option : **3**

Section : **English Language and Comprehension**

Q.1 Parts of the following sentence have been given as options. Select the option that contains an error.

This is the book whom I wanted to buy.

Ans

✗ 1. the book

✗ 2. wanted to buy.

✓ 3. whom I

✗ 4. This is

Question ID : **264330166080**
Option 1 ID : **264330651396**
Option 2 ID : **264330651398**
Option 3 ID : **264330651397**
Option 4 ID : **264330651395**
Status : **Answered**
Chosen Option : **3**

Prepp
Your Personal Exams Guide

Q.2 **Parts of the following sentence have been given as options. Select the option that contains an error.**
Everyone should respect those parents, teachers, and elders.

Ans
✗ 1. and elders.
✗ 2. parents, teachers,
✓ 3. respect those
✗ 4. Everyone should

Question ID : **264330163984**
Option 1 ID : **264330643190**
Option 2 ID : **264330643189**
Option 3 ID : **264330643188**
Option 4 ID : **264330643187**
Status : **Answered**
Chosen Option : **3**

Q.3 **The following sentence has been divided into four parts. One of them contains an error. Select the part that contains the error from the given options. .**

They were / married happily / before she / quit her job.
A B C D

Ans
✓ 1. B
✗ 2. D
✗ 3. C
✗ 4. A

Question ID : **264330162634**
Option 1 ID : **264330637866**
Option 2 ID : **264330637865**
Option 3 ID : **264330637863**
Option 4 ID : **264330637864**
Status : **Answered**
Chosen Option : **4**

Q.4 **Parts of the following sentence have been given as options. Select the option that contains an error.**
The speaker's emphasiss is on the present-day problems that are being faced by ordinary men of India.

Ans
✗ 1. that are being faced
✗ 2. on the present-day problems
✗ 3. by ordinary men of India
✓ 4. The speaker's emphasiss is

Question ID : **264330170949**
Option 1 ID : **264330670425**
Option 2 ID : **264330670424**
Option 3 ID : **264330670426**
Option 4 ID : **264330670423**
Status : **Answered**
Chosen Option : **1**

Prepp
Your Personal Exams Guide

Q.5 **The given sentence has an error which has been underlined. The underlined word is given as options with some changes. Select the option that rectifies the error.**
She <u>vaccillates</u> a lot while making any decision.

Ans
✗ 1. vasillates
✗ 2. vacillattes
✓ 3. vacillates
✗ 4. vacilates

Question ID : **264330170950**
Option 1 ID : **264330670427**
Option 2 ID : **264330670428**
Option 3 ID : **264330670430**
Option 4 ID : **264330670429**
Status : **Answered**
Chosen Option : **3**

Q.6 **Select the most appropriate option to fill in the blank.**

By this time tomorrow, I _____ the work assigned to me.

Ans
✗ 1. will have did
✗ 2. will do
✓ 3. will have done
✗ 4. will be done

Question ID : **264330166088**
Option 1 ID : **264330651428**
Option 2 ID : **264330651430**
Option 3 ID : **264330651427**
Option 4 ID : **264330651429**
Status : **Answered**
Chosen Option : **3**

Q.7 **Select the most appropriate phrasal verb to fill in the blank. .**

_____ that thought. It will be a great idea someday.

Ans
✓ 1. Hold onto
✗ 2. Hold to
✗ 3. Hold on
✗ 4. Hold against

Question ID : **264330162645**
Option 1 ID : **264330637907**
Option 2 ID : **264330637909**
Option 3 ID : **264330637908**
Option 4 ID : **264330637910**
Status : **Answered**
Chosen Option : **1**

Prepp
Your Personal Exams Guide

Q.8 **Select the option that expresses the given sentence in indirect speech.**
He said, "Two and two make four."

Ans
✗ 1. He says that two and two made four.
✓ 2. He said that two and two make four.
✗ 3. He says that two and two make four.
✗ 4. He said that two and two made four.

Question ID : **264330167397**
Option 1 ID : **264330656574**
Option 2 ID : **264330656571**
Option 3 ID : **264330656572**
Option 4 ID : **264330656573**
Status : **Answered**
Chosen Option : **2**

Q.9 **Select the option that expresses the given sentence in active voice.**

The award was presented to her by the director.

Ans
✗ 1. She presented the award to the director.
✗ 2. The award presented to her by the director.
✓ 3. The director presented the award to her.
✗ 4. She was presenting the award to the director.

Question ID : **264330167316**
Option 1 ID : **264330656259**
Option 2 ID : **264330656262**
Option 3 ID : **264330656261**
Option 4 ID : **264330656260**
Status : **Answered**
Chosen Option : **3**

Q.10 **Read the given sentence carefully and fill in the blank by selecting the correct synonym of the word given in the brackets.**
The authority refused to pay any heed to the _____ demands made by the workers. (Trivial)

Ans
✗ 1. conceited
✗ 2. idiotic
✓ 3. insignificant
✗ 4. majestic

Question ID : **264330171641**
Option 1 ID : **264330673175**
Option 2 ID : **264330673176**
Option 3 ID : **264330673177**
Option 4 ID : **264330673178**
Status : **Answered**
Chosen Option : **3**

Prepp
Your Personal Exams Guide

Q.11 Select the option that can be used as a one-word substitute for the underlined part of the given sentence.
There is a <u>place for grains</u> in the backyard of this house.

Ans
✗ 1. apiary
✗ 2. archive
✓ 3. granary
✗ 4. dormitory

Question ID : **264330170339**
Option 1 ID : **264330668016**
Option 2 ID : **264330668018**
Option 3 ID : **264330668015**
Option 4 ID : **264330668017**
Status : **Answered**
Chosen Option : **3**

Q.12 Select the option that expresses the following sentence in active voice.

By whom were you taught English grammar and composition?

Ans
✗ 1. Who has taught you English grammar and composition?
✗ 2. Whom taught you English grammar and composition?
✗ 3. Who had taught you English grammar and composition?
✓ 4. Who taught you English grammar and composition?

Question ID : **264330164766**
Option 1 ID : **264330646203**
Option 2 ID : **264330646205**
Option 3 ID : **264330646204**
Option 4 ID : **264330646206**
Status : **Answered**
Chosen Option : **4**

Q.13 Select the most appropriate option in direct speech.

Ans
✓ 1. The principal said to me, “You are in-charge of the admission cell.”
✗ 2. The principal say me, “You are in-charge of the admission cell.”
✗ 3. The principal said to I, “You are in-charge of the admission cell.”
✗ 4. The principal said me, You are in-charge of the admission cell.

Question ID : **264330171902**
Option 1 ID : **264330674199**
Option 2 ID : **264330674200**
Option 3 ID : **264330674201**
Option 4 ID : **264330674202**
Status : **Answered**
Chosen Option : **1**

Prepp
Your Personal Exams Guide

Q.14 Select the sentence which gives the most appropriate meaning of the given idiom.

Bite the bullet

Ans
✗ 1. The children played in the park on a sunny day.
✓ 2. Despite the pain, Sarah decided to go ahead with the surgery.
✗ 3. The chef prepared a delicious meal for the guests.
✗ 4. Jack and Jill went up the hill to fetch a pail of water.

Question ID : **264330167830**
Option 1 ID : **264330658274**
Option 2 ID : **264330658271**
Option 3 ID : **264330658272**
Option 4 ID : **264330658273**
Status : **Answered**
Chosen Option : **2**

Q.15 Select the option that arranges the given words to form a grammatically correct and meaningful sentence.
The students eagerly their awaited results.

Ans
✗ 1. The students their eagerly awaited results.
✗ 2. The awaited eagerly results their students.
✗ 3. Eagerly awaited the students their results.
✓ 4. The students eagerly awaited their results.

Question ID : **264330166269**
Option 1 ID : **264330652145**
Option 2 ID : **264330652143**
Option 3 ID : **264330652146**
Option 4 ID : **264330652144**
Status : **Answered**
Chosen Option : **4**

Q.16 Select the most appropriate option to fill in the blank.
Robin watched as the smoke _____ steadily from the chimney.

Ans
✗ 1. hung
✓ 2. rose
✗ 3. left
✗ 4. went

Question ID : **264330171636**
Option 1 ID : **264330673156**
Option 2 ID : **264330673155**
Option 3 ID : **264330673158**
Option 4 ID : **264330673157**
Status : **Answered**
Chosen Option : **2**

Prepp
Your Personal Exams Guide

Q.17 **Select the most appropriate option in the superlative degree that can substitute the underlined segment in the given sentence.**

This is the <u>challenge</u> task I have ever encountered.

Ans
✗ 1. more challenging
✓ 2. most challenging
✗ 3. challenging
✗ 4. much challenging

Question ID : **264330162611**
Option 1 ID : **264330637771**
Option 2 ID : **264330637773**
Option 3 ID : **264330637774**
Option 4 ID : **264330637772**
Status : **Answered**
Chosen Option : **2**

Q.18 **The following sentence has been divided into parts. One of them may contain an error. Select the part that contains the error from the given options. If you don't find any error, mark 'No error' as your answer.**
They want to live in first floor of this building.

Ans
✗ 1. They want to
✗ 2. of this building
✗ 3. No error
✓ 4. live in first floor

Question ID : **264330172317**
Option 1 ID : **264330675823**
Option 2 ID : **264330675825**
Option 3 ID : **264330675826**
Option 4 ID : **264330675824**
Status : **Answered**
Chosen Option : **3**

Q.19 **Select the option that can be used as a one-word substitute for the underlined phrase in the following sentence.**
She was known for her <u>ability to communicate effectively and express herself clearly in writing and speaking.</u>

Ans
✗ 1. incoherence
✓ 2. articulation
✗ 3. mumbling
✗ 4. rambling

Question ID : **264330166261**
Option 1 ID : **264330652113**
Option 2 ID : **264330652111**
Option 3 ID : **264330652114**
Option 4 ID : **264330652112**
Status : **Answered**
Chosen Option : **2**

Prepp
Your Personal Exams Guide

Q.20 Select the option that expresses the given sentence in indirect speech.
He said, "I bought this book for my brother."

Ans
✗ 1. He said that he buy this book for his brother.
✓ 2. He said that he had bought that book for his brother.
✗ 3. He said that he has bought this book for his brother.
✗ 4. He said that he bought this book for his brother.

Question ID : **264330167400**
Option 1 ID : **264330656586**
Option 2 ID : **264330656585**
Option 3 ID : **264330656584**
Option 4 ID : **264330656583**
Status : **Answered**
Chosen Option : **2**

Q.21 Select the option that expresses the given sentence in passive voice.

Access denied.

Ans
✓ 1. Let the access be denied.
✗ 2. Let it be known that access will be denied.
✗ 3. Access has been denied.
✗ 4. Access is being denied.

Question ID : **264330164417**
Option 1 ID : **264330644875**
Option 2 ID : **264330644878**
Option 3 ID : **264330644876**
Option 4 ID : **264330644877**
Status : **Not Answered**
Chosen Option : **--**

Q.22 The following sentence has been split into four segments. Identify the segment that contains a grammatical error.

We / has seen / that movie / before.

Ans
✓ 1. has seen
✗ 2. before
✗ 3. that movie
✗ 4. We

Question ID : **264330162608**
Option 1 ID : **264330637760**
Option 2 ID : **264330637762**
Option 3 ID : **264330637761**
Option 4 ID : **264330637759**
Status : **Answered**
Chosen Option : **1**

Prepp
Your Personal Exams Guide

Q.23 **Select the option that rectifies the underlined part of the given sentence. In case no correction is needed, select 'No correction required'.**
Ashoka was not only a great warrior but also a very <u>wiser</u> ruler.

Ans
✗ 1. more wise
✗ 2. No correction required
✗ 3. wisest
✓ 4. wise

Question ID : **264330164752**
Option 1 ID : **264330646148**
Option 2 ID : **264330646150**
Option 3 ID : **264330646149**
Option 4 ID : **264330646147**
Status : **Answered**
Chosen Option : **4**

Q.24 **The given sentence has an error. Choose the option that corrects the error**
Throw a rounder stone to create ripples in the water.

Ans
✗ 1. Throw the roundest stone to create ripples in the water.
✗ 2. Throw a more round stone to create ripples in the water.
✗ 3. Throw a more rounder stone to create ripples in the water.
✓ 4. Throw a round stone to create ripples in the water.

Question ID : **264330162641**
Option 1 ID : **264330637894**
Option 2 ID : **264330637892**
Option 3 ID : **264330637891**
Option 4 ID : **264330637893**
Status : **Answered**
Chosen Option : **4**

Q.25 **Select the option that rectifies the underlined part of the given sentence. In case no correction is needed, select 'No correction required'.**
Cinema provides <u>the most universal</u> entertainment.

Ans
✗ 1. No correction required
✓ 2. a universal
✗ 3. an universal
✗ 4. more universal

Question ID : **264330164754**
Option 1 ID : **264330646158**
Option 2 ID : **264330646156**
Option 3 ID : **264330646157**
Option 4 ID : **264330646155**
Status : **Answered**
Chosen Option : **2**

Prepp
Your Personal Exams Guide

Q.26 Select the option that will improve the underlined part of the following sentence.

He is taller and <u>most</u> handsome than his friend.

Ans
✗ 1. very more
✓ 2. more
✗ 3. the more
✗ 4. the most

Question ID : **264330166085**
Option 1 ID : **264330651418**
Option 2 ID : **264330651416**
Option 3 ID : **264330651417**
Option 4 ID : **264330651415**
Status : **Answered**
Chosen Option : **2**

Q.27 Select the most appropriate option to fill in the blank.
The girl was _____ as she was drenched in the rain.

Ans
✗ 1. bolt
✗ 2. gold
✓ 3. cold
✗ 4. tight

Question ID : **264330170940**
Option 1 ID : **264330670389**
Option 2 ID : **264330670388**
Option 3 ID : **264330670387**
Option 4 ID : **264330670390**
Status : **Answered**
Chosen Option : **3**

Q.28 Select the most appropriate option to fill in the blank.
You use an _____ to steer a boat.

Ans
✗ 1. are
✗ 2. or
✓ 3. oar
✗ 4. ore

Question ID : **264330162588**
Option 1 ID : **264330637682**
Option 2 ID : **264330637681**
Option 3 ID : **264330637680**
Option 4 ID : **264330637679**
Status : **Answered**
Chosen Option : **3**

Prepp
Your Personal Exams Guide

Q.29 Select the most appropriate idiom to fill in the blank.
Despite their differences, the two politicians decided to _____ and work together for the greater good.

Ans
✔ 1. bury the hatchet
✘ 2. burn the midnight oil
✘ 3. bark up the wrong tree
✘ 4. blow off steam

Question ID : **264330163591**
Option 1 ID : **264330641618**
Option 2 ID : **264330641615**
Option 3 ID : **264330641617**
Option 4 ID : **264330641616**
Status : **Answered**
Chosen Option : **1**

Comprehension:

In the following passage, some words have been deleted. Read the passage carefully and select the most appropriate option to fill in each blank.
The ongoing fight for social justice and equality continues to be a significant global 1. _____. Movements advocating for racial, gender and LGBTQ+ equality, as well as addressing systemic discrimination and injustice, have 2. _____ momentum in recent years. People are increasingly recognising the importance of dismantling structures that 3. _____ inequality and fostering inclusivity in all aspects of society. Calls for justice, representation and equal opportunities have sparked conversations and initiatives aimed at creating a more equitable world. It is crucial to 4. _____ in meaningful dialogue, challenge biases and actively promote diversity and to build a society where everyone has equal rights and opportunities.

SubQuestion No : 30

Q.30 Select the most appropriate option to fill in blank no. 1.

Ans
✘ 1. drift
✔ 2. focus
✘ 3. divergence
✘ 4. dispersion

Question ID : **264330171951**
Option 1 ID : **264330674381**
Option 2 ID : **264330674380**
Option 3 ID : **264330674379**
Option 4 ID : **264330674382**
Status : **Answered**
Chosen Option : **2**

Prepp
Your Personal Exam Guide

Prepp
Your Personal Exams Guide

Comprehension:

In the following passage, some words have been deleted. Read the passage carefully and select the most appropriate option to fill in each blank.
The ongoing fight for social justice and equality continues to be a significant global 1. _____. Movements advocating for racial, gender and LGBTQ+ equality, as well as addressing systemic discrimination and injustice, have 2. _____ momentum in recent years. People are increasingly recognising the importance of dismantling structures that 3. _____ inequality and fostering inclusivity in all aspects of society. Calls for justice, representation and equal opportunities have sparked conversations and initiatives aimed at creating a more equitable world. It is crucial to 4. _____ in meaningful dialogue, challenge biases and actively promote diversity and to build a society where everyone has equal rights and opportunities.

SubQuestion No : 31

Q.31 Select the most appropriate option to fill in blank no. 2.

Ans
✗ 1. invoked
✗ 2. scattered
✗ 3. provided
✓ 4. gained

Question ID : **264330171952**
Option 1 ID : **264330674383**
Option 2 ID : **264330674384**
Option 3 ID : **264330674385**
Option 4 ID : **264330674386**
Status : **Answered**
Chosen Option : **4**

Comprehension:

In the following passage, some words have been deleted. Read the passage carefully and select the most appropriate option to fill in each blank.
The ongoing fight for social justice and equality continues to be a significant global 1. _____. Movements advocating for racial, gender and LGBTQ+ equality, as well as addressing systemic discrimination and injustice, have 2. _____ momentum in recent years. People are increasingly recognising the importance of dismantling structures that 3. _____ inequality and fostering inclusivity in all aspects of society. Calls for justice, representation and equal opportunities have sparked conversations and initiatives aimed at creating a more equitable world. It is crucial to 4. _____ in meaningful dialogue, challenge biases and actively promote diversity and to build a society where everyone has equal rights and opportunities.

SubQuestion No : 32

Q.32 Select the most appropriate option to fill in blank no. 3.

Ans
✗ 1. cease
✓ 2. perpetuate
✗ 3. refract
✗ 4. terminate

Question ID : **264330171953**
Option 1 ID : **264330674388**
Option 2 ID : **264330674389**
Option 3 ID : **264330674390**
Option 4 ID : **264330674387**
Status : **Answered**
Chosen Option : **2**

Prepp
Your Personal Exams Guide

Comprehension:

In the following passage, some words have been deleted. Read the passage carefully and select the most appropriate option to fill in each blank.
The ongoing fight for social justice and equality continues to be a significant global 1. _____. Movements advocating for racial, gender and LGBTQ+ equality, as well as addressing systemic discrimination and injustice, have 2. _____ momentum in recent years. People are increasingly recognising the importance of dismantling structures that 3. _____ inequality and fostering inclusivity in all aspects of society. Calls for justice, representation and equal opportunities have sparked conversations and initiatives aimed at creating a more equitable world. It is crucial to 4. _____ in meaningful dialogue, challenge biases and actively promote diversity and to build a society where everyone has equal rights and opportunities.

SubQuestion No : 33

Q.33 Select the most appropriate option to fill in blank no. 4.

Ans
✔ 1. engage
✘ 2. coincide
✘ 3. evolve
✘ 4. manifest

Question ID : **264330171954**
Option 1 ID : **264330674393**
Option 2 ID : **264330674392**
Option 3 ID : **264330674391**
Option 4 ID : **264330674394**
Status : **Answered**
Chosen Option : **1**

Comprehension:

Read the given passage and answer the question that follows.
Steel is tough, and it can easily be shaped, cut or made into wire. Special alloys of steel can be made by adding small amounts of other metals such as aluminium, nickel and copper. Alloys give steel unusual hardness, toughness or ability to resist rust. Steel is often called the backbone of modern industry. Almost everything we use is either made of iron or steel or has been made with tools and machinery of these metals. Ships, trains, trucks and autos are made largely of steel. Even the safety pins and the needles you use are made from steel. Oil wells are drilled with steel machinery. Steel pipelines transport oil. Minerals are mined with steel equipment. Farm machines are mostly steel. Large buildings have steel framework.

SubQuestion No : 34

Q.34 Identify the structure of the passage.

Ans
✘ 1. Cause and effect
✘ 2. Sequential
✘ 3. Classification
✔ 4. Descriptive

Question ID : **264330168513**
Option 1 ID : **264330660876**
Option 2 ID : **264330660875**
Option 3 ID : **264330660877**
Option 4 ID : **264330660878**
Status : **Answered**
Chosen Option : **4**

Prepp
Your Personal Exams Guide

Comprehension:

Read the given passage and answer the question that follows.
Steel is tough, and it can easily be shaped, cut or made into wire. Special alloys of steel can be made by adding small amounts of other metals such as aluminium, nickel and copper. Alloys give steel unusual hardness, toughness or ability to resist rust. Steel is often called the backbone of modern industry. Almost everything we use is either made of iron or steel or has been made with tools and machinery of these metals. Ships, trains, trucks and autos are made largely of steel. Even the safety pins and the needles you use are made from steel. Oil wells are drilled with steel machinery. Steel pipelines transport oil. Minerals are mined with steel equipment. Farm machines are mostly steel. Large buildings have steel framework.

SubQuestion No : 35

Q.35 Why is steel often called the backbone of modern industry?

Ans
✔ 1. Steel is used in almost every tool and machinery.
✘ 2. Steel can be added with any material.
✘ 3. It is easy to make steel alloys.
✘ 4. Steel is tough.

Question ID : **264330168514**
Option 1 ID : **264330660881**
Option 2 ID : **264330660880**
Option 3 ID : **264330660882**
Option 4 ID : **264330660879**
Status : **Answered**
Chosen Option : **1**

Comprehension:

Read the given passage and answer the question that follows.
Steel is tough, and it can easily be shaped, cut or made into wire. Special alloys of steel can be made by adding small amounts of other metals such as aluminium, nickel and copper. Alloys give steel unusual hardness, toughness or ability to resist rust. Steel is often called the backbone of modern industry. Almost everything we use is either made of iron or steel or has been made with tools and machinery of these metals. Ships, trains, trucks and autos are made largely of steel. Even the safety pins and the needles you use are made from steel. Oil wells are drilled with steel machinery. Steel pipelines transport oil. Minerals are mined with steel equipment. Farm machines are mostly steel. Large buildings have steel framework.

SubQuestion No : 36

Q.36 What is the tone of the passage?

Ans
✘ 1. Critical
✔ 2. Informative
✘ 3. Judgemental
✘ 4. Ironical

Question ID : **264330168515**
Option 1 ID : **264330660886**
Option 2 ID : **264330660885**
Option 3 ID : **264330660884**
Option 4 ID : **264330660883**
Status : **Answered**
Chosen Option : **3**

Prepp
Your Personal Exams Guide

Comprehension:

Read the given passage and answer the question that follows.
Steel is tough, and it can easily be shaped, cut or made into wire. Special alloys of steel can be made by adding small amounts of other metals such as aluminium, nickel and copper. Alloys give steel unusual hardness, toughness or ability to resist rust. Steel is often called the backbone of modern industry. Almost everything we use is either made of iron or steel or has been made with tools and machinery of these metals. Ships, trains, trucks and autos are made largely of steel. Even the safety pins and the needles you use are made from steel. Oil wells are drilled with steel machinery. Steel pipelines transport oil. Minerals are mined with steel equipment. Farm machines are mostly steel. Large buildings have steel framework.

SubQuestion No : 37

Q.37 Select an appropriate title for the passage from the given options.

Ans
✔ 1. Steel Industry
✘ 2. Mineral ores
✘ 3. Manufacturing
✘ 4. Resources of Steel

Question ID : **264330168512**
Option 1 ID : **264330660871**
Option 2 ID : **264330660873**
Option 3 ID : **264330660872**
Option 4 ID : **264330660874**
Status : **Answered**
Chosen Option : **1**

Comprehension:

Read the given passage carefully and answer the question that follows.
The discovery of a new bird species has sparked excitement among ornithologists and bird enthusiasts worldwide. The bird, named the Sapphire-winged Warbler, discovered in a remote tropical island's rainforests, is a unique bird with vibrant blue feathers and a distinctive melodic song. Birdwatchers and nature enthusiasts have been flocking to the island in hopes of catching a glimpse of this elusive and captivating creature. The discovery of the Sapphire-winged Warbler highlights the importance of preserving and protecting habitats. Amidst the excitement surrounding the discovery of the Sapphire-winged Warbler, researchers have embarked on a mission to uncover the bird's migratory patterns. Equipped with satellite tracking devices, they aim to trace the remarkable journey of this species across vast distances. By unravelling its migratory routes and stopover locations, scientists hope to gain insight into the challenges the Sapphire-winged Warbler faces during its arduous travels. The local community on the tropical island has embraced the newfound avian resident with great enthusiasm. Efforts are underway to raise awareness about the importance of conservation and to create protected areas that ensure the continued existence of this exquisite species.

SubQuestion No : 38

Q.38 Select the most appropriate title for the given passage.

Ans
✔ 1. The Migratory Journey of the Sapphire-winged Warbler
✘ 2. Conservation Efforts in Tropical Rainforests
✘ 3. The Unique Features of the Sapphire-winged Warbler
✘ 4. The Curious Behaviour of Birds in Remote Islands

Question ID : **264330171941**
Option 1 ID : **264330674343**
Option 2 ID : **264330674344**
Option 3 ID : **264330674345**
Option 4 ID : **264330674346**
Status : **Answered**
Chosen Option : **3**

Prepp
Your Personal Exams Guide

Comprehension:

Read the given passage carefully and answer the question that follows.
The discovery of a new bird species has sparked excitement among ornithologists and bird enthusiasts worldwide. The bird, named the Sapphire-winged Warbler, discovered in a remote tropical island's rainforests, is a unique bird with vibrant blue feathers and a distinctive melodic song. Birdwatchers and nature enthusiasts have been flocking to the island in hopes of catching a glimpse of this elusive and captivating creature. The discovery of the Sapphire-winged Warbler highlights the importance of preserving and protecting habitats. Amidst the excitement surrounding the discovery of the Sapphire-winged Warbler, researchers have embarked on a mission to uncover the bird's migratory patterns. Equipped with satellite tracking devices, they aim to trace the remarkable journey of this species across vast distances. By unravelling its migratory routes and stopover locations, scientists hope to gain insight into the challenges the Sapphire-winged Warbler faces during its arduous travels. The local community on the tropical island has embraced the newfound avian resident with great enthusiasm. Efforts are underway to raise awareness about the importance of conservation and to create protected areas that ensure the continued existence of this exquisite species.

SubQuestion No : 39

Q.39 Which statement best reflects a fact mentioned in the given passage?

Ans
✗ 1. The Sapphire-winged Warbler is the largest bird species in the avian kingdom.

✗ 2. Schools on the island organise annual bird-watching competitions.

✗ 3. The Sapphire-winged Warbler is the only bird species on the tropical island.

✓ 4. Researchers are using satellite tracking devices to study the bird's migratory patterns.

Question ID : **264330171942**
Option 1 ID : **264330674350**
Option 2 ID : **264330674348**
Option 3 ID : **264330674347**
Option 4 ID : **264330674349**
Status : **Answered**
Chosen Option : **4**

Comprehension:

Read the given passage carefully and answer the question that follows.
The discovery of a new bird species has sparked excitement among ornithologists and bird enthusiasts worldwide. The bird, named the Sapphire-winged Warbler, discovered in a remote tropical island's rainforests, is a unique bird with vibrant blue feathers and a distinctive melodic song. Birdwatchers and nature enthusiasts have been flocking to the island in hopes of catching a glimpse of this elusive and captivating creature. The discovery of the Sapphire-winged Warbler highlights the importance of preserving and protecting habitats. Amidst the excitement surrounding the discovery of the Sapphire-winged Warbler, researchers have embarked on a mission to uncover the bird's migratory patterns. Equipped with satellite tracking devices, they aim to trace the remarkable journey of this species across vast distances. By unravelling its migratory routes and stopover locations, scientists hope to gain insight into the challenges the Sapphire-winged Warbler faces during its arduous travels. The local community on the tropical island has embraced the newfound avian resident with great enthusiasm. Efforts are underway to raise awareness about the importance of conservation and to create protected areas that ensure the continued existence of this exquisite species.

SubQuestion No : 40

Q.40 Identify the most appropriate ANTONYM of the word 'stare' from the passage.

Ans
✗ 1. Arduousness

✗ 2. Vibrancy

✗ 3. Excitement

✓ 4. Glimpse

Question ID : **264330171944**
Option 1 ID : **264330674355**
Option 2 ID : **264330674356**
Option 3 ID : **264330674357**
Option 4 ID : **264330674358**
Status : **Answered**
Chosen Option : **4**

Prepp
Your Personal Exams Guide

Comprehension:

Read the given passage carefully and answer the question that follows.
The discovery of a new bird species has sparked excitement among ornithologists and bird enthusiasts worldwide. The bird, named the Sapphire-winged Warbler, discovered in a remote tropical island's rainforests, is a unique bird with vibrant blue feathers and a distinctive melodic song. Birdwatchers and nature enthusiasts have been flocking to the island in hopes of catching a glimpse of this elusive and captivating creature. The discovery of the Sapphire-winged Warbler highlights the importance of preserving and protecting habitats. Amidst the excitement surrounding the discovery of the Sapphire-winged Warbler, researchers have embarked on a mission to uncover the bird's migratory patterns. Equipped with satellite tracking devices, they aim to trace the remarkable journey of this species across vast distances. By unravelling its migratory routes and stopover locations, scientists hope to gain insight into the challenges the Sapphire-winged Warbler faces during its arduous travels. The local community on the tropical island has embraced the newfound avian resident with great enthusiasm. Efforts are underway to raise awareness about the importance of conservation and to create protected areas that ensure the continued existence of this exquisite species.

SubQuestion No : 41

Q.41 Based on the given passage, which of the following inferences can be made?

Ans
✔ 1. The discovery of the Sapphire-winged Warbler has sparked global interest in birdwatching.
✘ 2. The Sapphire-winged Warbler is an aggressive and territorial bird species.
✘ 3. Conservation efforts are solely focused on protecting the Sapphire-winged Warbler.
✘ 4. The scientific community has lost interest in studying avian species.

Question ID : **264330171943**
Option 1 ID : **264330674354**
Option 2 ID : **264330674351**
Option 3 ID : **264330674352**
Option 4 ID : **264330674353**
Status : **Answered**
Chosen Option : **1**

Comprehension:

Read the given passage and answer the question that follows.

On woody plants known as vines, luscious, smooth-skinned berries called grapes grow in dense clusters. In particular, grapes are grown in France, Italy, Spain, Australia, Chile, Romania, Georgia, South Africa and California, all of which have warm summers and moderate winters. Table grapes are larger and sweeter grapes that are intended for fresh consumption. To create wine, 80% of the grapes are crushed. The fermentation process turns grapes into wine. To make raisins, grapes must also be dried.
Grapes ripen in the area of California in August. They are cut from the vines and left on trays to dry for two to three weeks. So, to transform them into raisins, they are further cooked and steeped in particular treatments. According to studies, one acre of grapes can make roughly 15,000 glasses of wine on average. Grapes of the Thompson, Flame, Ruby, Perlette and Tokay varieties are popular.

SubQuestion No : 42

Q.42 What does the fermentation process do?

Ans
✘ 1. Turns grapes into raisins
✘ 2. Makes grapes larger
✘ 3. Crushes the grapes
✔ 4. Turns grapes into wine

Question ID : **264330168528**
Option 1 ID : **264330660928**
Option 2 ID : **264330660930**
Option 3 ID : **264330660929**
Option 4 ID : **264330660927**
Status : **Answered**
Chosen Option : **4**

Prepp
Your Personal Exams Guide

Comprehension:

Read the given passage and answer the question that follows.

On woody plants known as vines, luscious, smooth-skinned berries called grapes grow in dense clusters. In particular, grapes are grown in France, Italy, Spain, Australia, Chile, Romania, Georgia, South Africa and California, all of which have warm summers and moderate winters. Table grapes are larger and sweeter grapes that are intended for fresh consumption. To create wine, 80% of the grapes are crushed. The fermentation process turns grapes into wine. To make raisins, grapes must also be dried.
Grapes ripen in the area of California in August. They are cut from the vines and left on trays to dry for two to three weeks. So, to transform them into raisins, they are further cooked and steeped in particular treatments. According to studies, one acre of grapes can make roughly 15,000 glasses of wine on average. Grapes of the Thompson, Flame, Ruby, Perlette and Tokay varieties are popular.

SubQuestion No : 43

Q.43 Based on your reading of the passage, select the most appropriate word which best describes 'luscious'.

Ans
✗ 1. Smooth
✗ 2. Soft
✓ 3. Juicy
✗ 4. Large

Question ID : **264330168530**
Option 1 ID : **264330660935**
Option 2 ID : **264330660936**
Option 3 ID : **264330660938**
Option 4 ID : **264330660937**
Status : **Answered**
Chosen Option : **3**

Comprehension:

Read the given passage and answer the question that follows.

On woody plants known as vines, luscious, smooth-skinned berries called grapes grow in dense clusters. In particular, grapes are grown in France, Italy, Spain, Australia, Chile, Romania, Georgia, South Africa and California, all of which have warm summers and moderate winters. Table grapes are larger and sweeter grapes that are intended for fresh consumption. To create wine, 80% of the grapes are crushed. The fermentation process turns grapes into wine. To make raisins, grapes must also be dried.
Grapes ripen in the area of California in August. They are cut from the vines and left on trays to dry for two to three weeks. So, to transform them into raisins, they are further cooked and steeped in particular treatments. According to studies, one acre of grapes can make roughly 15,000 glasses of wine on average. Grapes of the Thompson, Flame, Ruby, Perlette and Tokay varieties are popular.

SubQuestion No : 44

Q.44 In which region do grapes ripen in August?

Ans
✗ 1. Chile
✓ 2. California
✗ 3. France
✗ 4. Australia

Question ID : **264330168527**
Option 1 ID : **264330660924**
Option 2 ID : **264330660925**
Option 3 ID : **264330660926**
Option 4 ID : **264330660923**
Status : **Answered**
Chosen Option : **2**

Prepp
Your Personal Exams Guide

Comprehension:

Read the given passage and answer the question that follows.

On woody plants known as vines, luscious, smooth-skinned berries called grapes grow in dense clusters. In particular, grapes are grown in France, Italy, Spain, Australia, Chile, Romania, Georgia, South Africa and California, all of which have warm summers and moderate winters. Table grapes are larger and sweeter grapes that are intended for fresh consumption. To create wine, 80% of the grapes are crushed. The fermentation process turns grapes into wine. To make raisins, grapes must also be dried.
Grapes ripen in the area of California in August. They are cut from the vines and left on trays to dry for two to three weeks. So, to transform them into raisins, they are further cooked and steeped in particular treatments. According to studies, one acre of grapes can make roughly 15,000 glasses of wine on average. Grapes of the Thompson, Flame, Ruby, Perlette and Tokay varieties are popular.

SubQuestion No : 45

Q.45 Select the most appropriate title for the passage.

Ans
✔ 1. Grapes and its uses
✘ 2. Grapes and world
✘ 3. Wine making
✘ 4. Varieties of grapes

Question ID : **264330168529**
Option 1 ID : **264330660933**
Option 2 ID : **264330660934**
Option 3 ID : **264330660931**
Option 4 ID : **264330660932**
Status : **Answered**
Chosen Option : **3**

Section : **General Awareness**

Q.1 Who was the second vice-President of India?

Ans
✘ 1. VV Giri
✘ 2. Krishna Kant
✔ 3. Dr Zakir Hussain
✘ 4. Dr S Radhakrishnan

Question ID : **264330171901**
Option 1 ID : **264330674196**
Option 2 ID : **264330674198**
Option 3 ID : **264330674197**
Option 4 ID : **264330674195**
Status : **Answered**
Chosen Option : **3**

Prepp
Your Personal Exams Guide

Q.2 Match the following

Characteristics/Other Name	Name of River
A. Area of Badland topography	1. Godavari
B. Vridh Ganga	2. Brahmaputra
C. Tsangpo	3. Kosi
D. Sorrow of Bihar	4. Chambal

Ans
✗ 1. A-4, B-1, C-3, D-2
✗ 2. A-1, B-4, C-2, D-3
✗ 3. A-4, B-2, C-1, D-3
✓ 4. A-4, B-1, C-2, D-3

Question ID : **264330172292**
Option 1 ID : **264330675729**
Option 2 ID : **264330675728**
Option 3 ID : **264330675730**
Option 4 ID : **264330675727**
Status : **Answered**
Chosen Option : **4**

Q.3
Which of the following options represents the total income earned by individuals from all the sources before deduction of personal income taxes?

Ans
✗ 1. Disposable income
✓ 2. Personal income
✗ 3. Gross income
✗ 4. National income

Question ID : **264330172912**
Option 1 ID : **264330678172**
Option 2 ID : **264330678173**
Option 3 ID : **264330678174**
Option 4 ID : **264330678171**
Status : **Answered**
Chosen Option : **3**

Prepp
Your Personal Exam Guide

Prepp
Your Personal Exams Guide

Q.4 Match List-I with List-II.

List-I	(Chemical compound)	List-II	(Spices)
A.	Curcuminoids	1.	Cardamom
B.	1,8-cineole	2.	Black pepper
C.	Eugenol	3.	Turmeric
D.	Piperine	4.	Cloves

Ans

✗ 1.

A	B	C	D
4	3	2	1

✓ 2.

A	B	C	D
3	1	4	2

✗ 3.

A	B	C	D
3	1	2	4

✗ 4.

A	B	C	D
1	4	3	2

Question ID : **264330172047**
Option 1 ID : **264330674765**
Option 2 ID : **264330674763**
Option 3 ID : **264330674766**
Option 4 ID : **264330674764**
Status : **Answered**
Chosen Option : **2**

Q.5 According to which of the following foreign travellers did Dhruvasena II attend Harsha's assembly at Prayag (Allahabad)?

Ans

✗ 1. Marco Polo

✓ 2. Hiuen Tsang

✗ 3. Fa-Hien

✗ 4. Itsing

Question ID : **264330171274**
Option 1 ID : **264330671714**
Option 2 ID : **264330671711**
Option 3 ID : **264330671713**
Option 4 ID : **264330671712**
Status : **Not Answered**
Chosen Option : **--**

Q.6 The Constitution (Scheduled Tribes) Order (Fourth Amendment) Bill, 2022 was passed in Rajya Sabha in December 2022. It seeks to amend the Constitution (Scheduled Tribes) Order, 1950, with respect to its application to the State of _____.

Ans

✓ 1. Karnataka

✗ 2. Rajasthan

✗ 3. Goa

✗ 4. Manipur

Question ID : **264330171912**
Option 1 ID : **264330674238**
Option 2 ID : **264330674235**
Option 3 ID : **264330674236**
Option 4 ID : **264330674237**
Status : **Not Answered**
Chosen Option : **--**

Prepp
Your Personal Exams Guide

Q.7 Match the following subject matters with their concerned Articles.

a	b
1. Superintendence, direction and control of elections to be vested in an Election commission	A) Article 329
2. Power of parliament to make provision with respect to election to legislature	B) Article 324
3. Bar of interference by courts in electoral matters	C) Article 327

Ans
✗ 1. 1-C, 2-B, 3-A
✗ 2. 1-A, 2-C, 3-B
✗ 3. 1-A, 2-B, 3-C
✓ 4. 1-B, 2-C, 3-A

Question ID : **264330173727**
Option 1 ID : **264330681373**
Option 2 ID : **264330681374**
Option 3 ID : **264330681372**
Option 4 ID : **264330681371**
Status : **Answered**
Chosen Option : **4**

Q.8 Match the positions in List I with the states in List II, related to the 36th National Games 2022, and select the correct answer from the codes below.

List I (Positions)	List II (States)
A I position in medal tally	(i) Maharashtra
B II position in medal tally	(ii) Haryana
C III position in medal tally	(iii) Karnataka
D IV position in medal tally	(iv) Services sports control board

Ans
✗ 1. A-i, B-iii, C-ii, D-iv
✓ 2. A-iv, B-i, C-ii, D-iii
✗ 3. A-i, B-ii, C-iii, D-iv
✗ 4. A-ii, B-i, C-iii, D-iv

Question ID : **264330172335**
Option 1 ID : **264330675893**
Option 2 ID : **264330675892**
Option 3 ID : **264330675894**
Option 4 ID : **264330675891**
Status : **Answered**
Chosen Option : **2**

Prepp
Your Personal Exams Guide

Q.9 **Which of the following are some regions in the world, known for their thriving citrus fruit production?**

Ans
✗ 1. Africa
✗ 2. Equatorial regions
✗ 3. Caribbean
✓ 4. Mediterranean regions

Question ID : **264330167795**
Option 1 ID : **264330658134**
Option 2 ID : **264330658131**
Option 3 ID : **264330658133**
Option 4 ID : **264330658132**
Status : **Answered**
Chosen Option : **4**

Q.10 **Based on current scientific knowledge, it is currently postulated that the Earth has an estimated age of:**

Ans
✓ 1. about 4,50,00,00,000 years
✗ 2. about 95,00,00, 00 years
✗ 3. about 45,00,000 years
✗ 4. about 65,00,000 years

Question ID : **264330167796**
Option 1 ID : **264330658136**
Option 2 ID : **264330658138**
Option 3 ID : **264330658135**
Option 4 ID : **264330658137**
Status : **Answered**
Chosen Option : **1**

Q.11 **What kind of energy is associated with falling coconuts, speeding cars, rolling stones and flying aircraft?**

Ans
✗ 1. Potential energy
✓ 2. Kinetic Energy
✗ 3. Radiant energy
✗ 4. Elastic energy

Question ID : **264330172096**
Option 1 ID : **264330674962**
Option 2 ID : **264330674961**
Option 3 ID : **264330674960**
Option 4 ID : **264330674959**
Status : **Answered**
Chosen Option : **2**

Prepp
Your Personal Exams Guide

Q.12 Match the following details regarding Phase-I of Bharatmala Project.

	Scheme		Targeted Length (in km)
A.	Economic corridors	1.	9000
B.	Border and international connectivity roads	2.	2000
C.	Expressways	3.	800
D.	Inter-corridors and feeder roads	4.	6000

Ans
✗ 1. A-1, B-3, C-2, D-4
✗ 2. A-4, B-2, C-3, D-1
✓ 3. A-1, B-2, C-3, D-4
✗ 4. A-1, B-2, C-4, D-3

Question ID : **264330171993**
Option 1 ID : **264330674547**
Option 2 ID : **264330674548**
Option 3 ID : **264330674550**
Option 4 ID : **264330674549**
Status : **Answered**
Chosen Option : **1**

Q.13 In September 2022, the Government of _____ decided to launch a campaign aimed at women's safety titled 'Hamar Beti Hamar Maan' (our daughter, our honour). Its focus will be creating awareness on safety measures among school- and college-going girls and prioritising registration and investigation of women-related crimes.

Ans
✗ 1. Bihar
✗ 2. Madhya Pradesh
✗ 3. Jharkhand
✓ 4. Chhattisgarh

Question ID : **264330171921**
Option 1 ID : **264330674271**
Option 2 ID : **264330674272**
Option 3 ID : **264330674274**
Option 4 ID : **264330674273**
Status : **Answered**
Chosen Option : **4**

Q.14 According to Census of India 2011, in which of the following states was the gap in the literacy rates of males and females, highest?

Ans
✗ 1. Meghalaya
✗ 2. Mizoram
✓ 3. Rajasthan
✗ 4. Kerala

Question ID : **264330172294**
Option 1 ID : **264330675735**
Option 2 ID : **264330675737**
Option 3 ID : **264330675738**
Option 4 ID : **264330675736**
Status : **Answered**
Chosen Option : **3**

Prepp
Your Personal Exams Guide

Q.15 Match the following Prime Ministers of India with the Five-Year Plans they initiated.

List-1 (Prime Ministers)	List-2 (Five-Year Plans)
i : Jawaharlal Nehru	a) Second Five-Year Plan
ii : Manmohan Singh	b) Tenth Five-Year Plan
iii: Atal Bihari Vajpayee	c) Eleventh Five-Year Plan

Ans
✗ 1. i-b, ii-c, iii-a
✗ 2. i-c, ii-b, iii-a
✗ 3. i-b, ii-a, iii-c
✓ 4. i-a, ii-c, iii-b

Question ID : **264330172916**
Option 1 ID : **264330678190**
Option 2 ID : **264330678189**
Option 3 ID : **264330678188**
Option 4 ID : **264330678187**
Status : **Answered**
Chosen Option : **4**

Q.16 Which Committee had suggested a penalty or punishment for the non-performance of Fundamental Duties?

Ans
✗ 1. Indira Gandhi Committee
✗ 2. Morarji Desai Committee
✗ 3. Verma Committee
✓ 4. Swaran Singh Committee

Question ID : **264330171898**
Option 1 ID : **264330674185**
Option 2 ID : **264330674186**
Option 3 ID : **264330674184**
Option 4 ID : **264330674183**
Status : **Not Answered**
Chosen Option : **--**

Q.17 Among the choices listed, which one is NOT a form of cancer?

Ans
✓ 1. Glaucoma
✗ 2. Carcinoma
✗ 3. Lymphoma
✗ 4. Sarcoma

Question ID : **264330166349**
Option 1 ID : **264330652458**
Option 2 ID : **264330652456**
Option 3 ID : **264330652455**
Option 4 ID : **264330652457**
Status : **Answered**
Chosen Option : **1**

Prepp
Your Personal Exams Guide

Q.18 **In September 2022,the _____ Assembly sets aside one day for women MLAs to speak about women issues such as safety, health, hygiene and education .**

Ans
✗ 1. Rajasthan
✗ 2. Punjab
✓ 3. Uttar Pradesh
✗ 4. Madhya Pradesh

Question ID : **264330171923**
Option 1 ID : **264330674280**
Option 2 ID : **264330674281**
Option 3 ID : **264330674282**
Option 4 ID : **264330674279**
Status : **Not Answered**
Chosen Option : **--**

Q.19 **Who among the following has written the 'Badshah Nama'?**

Ans
✗ 1. Babur
✓ 2. Abdul Hamid Lahori
✗ 3. Inayat Khan
✗ 4. Abul Fazl

Question ID : **264330171290**
Option 1 ID : **264330671777**
Option 2 ID : **264330671776**
Option 3 ID : **264330671778**
Option 4 ID : **264330671775**
Status : **Not Answered**
Chosen Option : **--**

Q.20 **What will be the average kinetic energy per molecule in SI units for an ideal gas at a temperature of 25°C?**

Ans
✗ 1. 9.17×10^{-22} J
✓ 2. 6.17×10^{-21} J
✗ 3. 7.17×10^{-20} J
✗ 4. 8.17×10^{-22} J

Question ID : **264330171742**
Option 1 ID : **264330673574**
Option 2 ID : **264330673571**
Option 3 ID : **264330673572**
Option 4 ID : **264330673573**
Status : **Not Answered**
Chosen Option : **--**

Q.21 **Which of the following is a possible criticism of privatisation?**

Ans
✗ 1. Expansion of bureaucracy and efficiency in public enterprises
✗ 2. Excessive government interference into private businesses
✓ 3. Limited access to essential services for marginalised populations
✗ 4. Reduced competition and innovation in the market

Question ID : **264330172915**
Option 1 ID : **264330678186**
Option 2 ID : **264330678185**
Option 3 ID : **264330678183**
Option 4 ID : **264330678184**
Status : **Answered**
Chosen Option : **3**

Prepp
Your Personal Exams Guide

Q.22 What are the elements in group zero commonly known as?

Ans
✗ 1. Reactive
✓ 2. Inert gases
✗ 3. Radioactive
✗ 4. Volatile

Question ID : **264330163737**
Option 1 ID : **264330642200**
Option 2 ID : **264330642202**
Option 3 ID : **264330642201**
Option 4 ID : **264330642199**
Status : **Answered**
Chosen Option : **2**

Q.23 Match List-I with List-II.

List-I	(Acid)	List-II	(Food Source)
A.	Carbonic acid	1.	Mustard oil
B.	Lauric acid	2.	Butter
C.	Butyric acid	3.	Soda Water
D.	Erucic acid	4.	Coconut milk

Ans

✗ 1.

A	B	C	D
1	4	2	3

✓ 2.

A	B	C	D
3	4	2	1

✗ 3.

A	B	C	D
2	3	1	4

✗ 4.

A	B	C	D
4	2	3	1

Question ID : **264330172046**
Option 1 ID : **264330674762**
Option 2 ID : **264330674760**
Option 3 ID : **264330674761**
Option 4 ID : **264330674759**
Status : **Answered**
Chosen Option : **2**

Prepp
Your Personal Exams Guide

Q.24 **Identify the INCORRECTLY matched pair(s) of the British Governor-Generals of India and the events with which they are associated.**

i) Lord Dalhousie – Revolt of 1857
ii) Lord Auckland – First Afghan War
iii) Lord Canning – Wood's Despatch 1854

Ans
✗ 1. Only (ii) and (iii)
✗ 2. Only (ii)
✓ 3. Only (i) and (iii)
✗ 4. Only (i)

Question ID : **264330171925**
Option 1 ID : **264330674290**
Option 2 ID : **264330674288**
Option 3 ID : **264330674289**
Option 4 ID : **264330674287**
Status : **Not Answered**
Chosen Option : **--**

Q.25 **Among the following diseases, which one is NOT inherited?**

Ans
✗ 1. Down syndrome
✗ 2. Cystic fibrosis
✓ 3. Malaria
✗ 4. Muscular dystrophy

Question ID : **264330166353**
Option 1 ID : **264330652474**
Option 2 ID : **264330652471**
Option 3 ID : **264330652473**
Option 4 ID : **264330652472**
Status : **Answered**
Chosen Option : **3**

Section : **Computer Knowledge Module**

Q.1 A/An _____ is an organisation that connects its subscriber's computer using modem to the Internet.

Ans
✗ 1. Uniform Resource Locator
✗ 2. Web Browser
✗ 3. Web Server
✓ 4. Internet Service Provider

Question ID : **264330183365**
Option 1 ID : **264330719183**
Option 2 ID : **264330719182**
Option 3 ID : **264330719181**
Option 4 ID : **264330719180**
Status : **Answered**
Chosen Option : **4**

Prepp
Your Personal Exams Guide

Q.2 Which of the following is an example of GUI-based user agent in email?

Ans
✗ 1. Elm
✗ 2. Mail
✗ 3. Pine
✓ 4. Netscape

Question ID : **264330183359**
Option 1 ID : **264330719158**
Option 2 ID : **264330719159**
Option 3 ID : **264330719157**
Option 4 ID : **264330719156**
Status : **Not Answered**
Chosen Option : **--**

Q.3 In MS Office 365, the Page Setup dialog box can be found under which of the following tabs?

Ans
✗ 1. Home
✗ 2. Draw
✓ 3. Layout
✗ 4. Insert

Question ID : **264330183362**
Option 1 ID : **264330719168**
Option 2 ID : **264330719171**
Option 3 ID : **264330719169**
Option 4 ID : **264330719170**
Status : **Answered**
Chosen Option : **3**

Q.4 When the sender and receiver of an email are on the same system, we need only _____ user agents.

Ans
✓ 1. two
✗ 2. three
✗ 3. four
✗ 4. six

Question ID : **264330183363**
Option 1 ID : **264330719172**
Option 2 ID : **264330719173**
Option 3 ID : **264330719174**
Option 4 ID : **264330719175**
Status : **Answered**
Chosen Option : **1**

Prepp
Your Personal Exams Guide

Q.5 In File Explorer of Windows 11, which of the following tabs includes the 'hidden items' option?

Ans
✗ 1. Home
✗ 2. File
✓ 3. View
✗ 4. Share

Question ID : **264330183357**
Option 1 ID : **264330719148**
Option 2 ID : **264330719149**
Option 3 ID : **264330719151**
Option 4 ID : **264330719150**
Status : **Answered**
Chosen Option : **3**

Q.6 What is the primary purpose of RAM (Random Access Memory) in a computer?

Ans
✗ 1. Storing permanent data and files
✗ 2. Providing long-term storage for programs
✓ 3. Providing temporary storage for data that the CPU is currently processing
✗ 4. Managing peripheral devices

Question ID : **264330183348**
Option 1 ID : **264330719112**
Option 2 ID : **264330719114**
Option 3 ID : **264330719115**
Option 4 ID : **264330719113**
Status : **Answered**
Chosen Option : **3**

Q.7 What is a cell in Microsoft Excel?

Ans
✗ 1. A separate file used to store data.
✗ 2. A single worksheet within a workbook.
✓ 3. The intersection of a row and a column in a worksheet.
✗ 4. A small diagram or chart.

Question ID : **264330183336**
Option 1 ID : **264330719067**
Option 2 ID : **264330719064**
Option 3 ID : **264330719066**
Option 4 ID : **264330719065**
Status : **Answered**
Chosen Option : **3**

Prepp
Your Personal Exams Guide

Q.8 Which networking device operates at Layer 2 of the OSI model and forwards data based on MAC addresses?

Ans
✔ 1. Switch
✘ 2. Hub
✘ 3. Firewall
✘ 4. Router

Question ID : **264330183354**
Option 1 ID : **264330719138**
Option 2 ID : **264330719137**
Option 3 ID : **264330719139**
Option 4 ID : **264330719136**
Status : **Not Answered**
Chosen Option : **--**

Q.9 Which backup device provides a convenient way to create system images and complete backups, but may require a lengthy restoration process?

Ans
✔ 1. Tape drive
✘ 2. Network-attached storage (NAS)
✘ 3. Solid-state drive (SSD)
✘ 4. DVD-RW disc

Question ID : **264330183349**
Option 1 ID : **264330719116**
Option 2 ID : **264330719119**
Option 3 ID : **264330719117**
Option 4 ID : **264330719118**
Status : **Not Answered**
Chosen Option : **--**

Q.10 In MS-Excel 2019, what does the SUM function do?

Ans
✘ 1. It multiplies the values in a range.
✔ 2. It adds up the values in a range.
✘ 3. It counts the number of cells in a range.
✘ 4. It finds the average of values in a range.

Question ID : **264330183338**
Option 1 ID : **264330719072**
Option 2 ID : **264330719074**
Option 3 ID : **264330719075**
Option 4 ID : **264330719073**
Status : **Answered**
Chosen Option : **2**

Prepp
Your Personal Exams Guide

Q.11 Which of the following is NOT an example of web browser?

Ans
✔ 1. Facebook
✘ 2. Apple Safari
✘ 3. Google Chrome
✘ 4. Opera

Question ID : **264330183364**
Option 1 ID : **264330719178**
Option 2 ID : **264330719179**
Option 3 ID : **264330719177**
Option 4 ID : **264330719176**
Status : **Answered**
Chosen Option : **1**

Q.12 What is the function of the cache memory in a computer's memory hierarchy?

Ans
✘ 1. To provide permanent storage for data and files.
✔ 2. To store frequently used data for faster access by the CPU.
✘ 3. To control the flow of data between the CPU and memory.
✘ 4. To manage the allocation of memory resources to different programs.

Question ID : **264330183352**
Option 1 ID : **264330719128**
Option 2 ID : **264330719130**
Option 3 ID : **264330719129**
Option 4 ID : **264330719131**
Status : **Answered**
Chosen Option : **2**

Q.13 What is the keyboard shortcut for 'Copy' in most Windows applications?

Ans
✘ 1. Ctrl + Z
✔ 2. Ctrl + C
✘ 3. Ctrl + X
✘ 4. Ctrl + V

Question ID : **264330183350**
Option 1 ID : **264330719123**
Option 2 ID : **264330719121**
Option 3 ID : **264330719120**
Option 4 ID : **264330719122**
Status : **Answered**
Chosen Option : **2**

Prepp
Your Personal Exams Guide

Q.14 What is a 'Firewall' in the context of network security?

Ans
✗ 1. A software application for managing files and folders.
✗ 2. A type of malware that spreads through email attachments.
✓ 3. A security mechanism that filters and controls network traffic.
✗ 4. A hardware device used to boost network performance.

Question ID : **264330183341**
Option 1 ID : **264330719086**
Option 2 ID : **264330719084**
Option 3 ID : **264330719087**
Option 4 ID : **264330719085**
Status : **Answered**
Chosen Option : **3**

Q.15 A high speed memory is placed between the Central Processing Unit (CPU) and the primary memory known as _____ memory.

Ans
✗ 1. read only
✗ 2. virtual
✓ 3. cache
✗ 4. secondary

Question ID : **264330183367**
Option 1 ID : **264330719189**
Option 2 ID : **264330719188**
Option 3 ID : **264330719191**
Option 4 ID : **264330719190**
Status : **Answered**
Chosen Option : **3**

Q.16 In computer registers, MAR stands for _____.

Ans
✗ 1. Main Access Register
✗ 2. Memory Access Register
✓ 3. Memory Address Register
✗ 4. Main Address Register

Question ID : **264330183366**
Option 1 ID : **264330719187**
Option 2 ID : **264330719185**
Option 3 ID : **264330719186**
Option 4 ID : **264330719184**
Status : **Answered**
Chosen Option : **3**

Prepp
Your Personal Exams Guide

Q.17 What is a 'Trojan' in the context of network security?

Ans

✗ 1.
A protocol used for secure communication between devices on a network.

✗ 2.
A program that monitors network traffic for security breaches.

✗ 3.
A type of firewall that protects against viruses and malware.

✓ 4.
Malicious software disguised as legitimate software to gain unauthorised access.

Question ID : **264330183355**
Option 1 ID : **264330719140**
Option 2 ID : **264330719142**
Option 3 ID : **264330719141**
Option 4 ID : **264330719143**
Status : **Answered**
Chosen Option : **4**

Q.18 In Microsoft Word, what is the purpose of the 'Print Preview' feature?

Ans

✗ 1. To insert images and graphics into the document.

✗ 2. To format the font and style of the document.

✗ 3. To check the spelling and grammar of the document.

✓ 4. To view how the document will appear when printed.

Question ID : **264330183340**
Option 1 ID : **264330719083**
Option 2 ID : **264330719081**
Option 3 ID : **264330719080**
Option 4 ID : **264330719082**
Status : **Answered**
Chosen Option : **4**

Q.19 In File Explorer of Windows 10, the keyboard shortcut 'Num Lock + Asterisk sign (*)' is used to _____.

Ans

✓ 1. display all subfolders under the selected folder

✗ 2. open the properties dialog box for the selected item

✗ 3. display the contents of the selected folder

✗ 4. collapse the selected folder

Question ID : **264330183373**
Option 1 ID : **264330719213**
Option 2 ID : **264330719215**
Option 3 ID : **264330719212**
Option 4 ID : **264330719214**
Status : **Not Answered**
Chosen Option : **--**

Prepp
Your Personal Exams Guide

Q.20 Which of the following is an example of the input device in a computer?

Ans

✗ 1. Monitor

✓ 2. Touchscreen

✗ 3. Printer

✗ 4. Speaker

Question ID : **264330183371**
Option 1 ID : **264330719207**
Option 2 ID : **264330719204**
Option 3 ID : **264330719206**
Option 4 ID : **264330719205**
Status : **Answered**
Chosen Option : **2**

Prepp
Your Personal Exam Guide