Instructions for Lab #6

The Geochemical Carbon Cycle

Jonathan Gilligan

Lab: Mar. 1; Due: Mar. 8

Contents

Carbon Cycle **1**

Running the GEOCARB model from R 2

Refresher on Plotting Several Variables 3

Modifying the Axes of a Plot 6

Exercises for Lab #6 **10**

Exercise 1: Weathering as a Function of CO_2 10

Exercise 2: The long-term fate of fossil fuel CO_2 11

Exercise 3 (Graduate Students Only): How the Land Plants Changed the Carbon Cycle . 12

Carbon Cycle

For the following exercises, you will use the GEOCARB model, which simulates the earth's carbon cycle.

The GEOCARB model has two time periods:

- First, it runs for 5 million years with the *"Spinup"* settings in order to bring the carbon cycle and climate into a steady state. Only the last 1000 years of the *spinup* are saved.
- Then, at time zero, it abruptly changes the parameters to the *"Simulation"* settings and also dumps a "spike" of CO_2 into the atmosphere and runs for another 2 million years with the new parameters to see how the climate and carbon cycle adjust to the new parameters and the CO_2 spike.

The quantities that are graphed in the online version of the model include:

`pCO2` is the concentration of CO_2 in the atmosphere, in parts per million.

`WeatC` is the rate of CO_2 being weathered from carbonate rocks and moved to the oceans.

`BurC` is the rate of carbonate being converted into limestone and buried on the ocean floor.

`WeatS` is the rate of SiO_2 being weathered from silicate rocks and moved to the oceans.

`Degas` is the rate at which CO_2 is released to the atmosphere by volcanic activity

`tCO2` is the total amount of CO_2 dissolved in the ocean, adding all of its forms:

$$\text{tco2} = [CO_2] + [H_2CO_3] + [HCO_3-] + [CO_3{}^{2-}].$$

`alk` is the ocean alkalinity: the total amount of acid (H^+) necessary to neutralize the carbonate and bicarbonate in the ocean. The detailed definition is complicated, but to a good approximation, $\text{alk} = [HCO_3-] + 2\,[CO_3{}^{2-}]$. This is not crucial for this lab.

`CO3` is the concentration of dissolved carbonate ($CO_3{}^{2-}$) in the ocean, in moles per cubic meter.

`d13Cocn` is the change in the fraction of the carbon-13 (^{13}C) isotope, relative to the more common carbon-12 (^{12}C) isotope, in the various forms of carbon dissolved in the ocean water.

`d13Catm` is the change in the fraction of ^{13}C, relative to ^{12}C in atmospheric CO_2.

`Tatm` is the average air temperature.

`Tocn` is the average temperature of ocean water.

Running the GEOCARB model from R

I have provided functions for running the GEOCARB model from R:

To run the model:

```
run_geocarb(co2_spike, filename, degas_spinup, degas_sim,
            plants_spinup, plants_sim, land_area_spinup, land_area_sim,
            delta_t2x, million_years_ago, mean_latitude_continents)
```

You need to specify `co2_spike` (the spike in CO_2 at time zero, measured in billions of tons of carbon).

The other parameters will take default values if you don't specify them, but you can override those defaults by giving the parameters a value.

The arguments to the function are:

`filename` an optional file to save the results of the run to. You can read them back in using the `read_geocarb()` function: `r run_geocarb(spike = 1000, filename = "test_run.txt") data = read_geocarb("test_run.txt")`

`degas_spinup` and `degas_sim` the rates of CO_2 degassing from volcanoes for the spinup and simulation phases, in trillions of molecules per year.

`plants_spinup` and `plants_sim` `TRUE` or `FALSE` values for whether to include the role of plants in weathering (their roots speed up weathering by making soil more permeable and by releasing CO_2 into the soil), and `land_area` is the total area of dry land, relative to today.

`land_area_spinup` and `land_area_sim` The amount of land area, compared to today (1.0 means the same amount of land as today).

`delta_t2x` The climate sensitivity (the amount warming for each time CO_2 is doubled), in degrees Celsius.

`million_years_ago` Simulate past climates when the sun was not as bright as today. The value of this variable is how many million years ago the year zero of the simulation should be. This is not currently working because of a bug in the web version of GEOCARB.

`mean_latitude_continents` The mean latitude, in degrees, of the continents.

The default values are: `degas` = 7.5, `plants` = `TRUE`, and `land_area` = 1 for both the spinup and the simulation.

The default value for `delta_t2x` is 3.0, `million_years_ago` is 0, and `mean_latitude_continents` is 30, which corresponds to today's world.

`mean_latitude_continents` and `land_area` allow you to explore conditions in earth's past, where the continents had different areas and were located in different parts of the world.

`million_years_ago` is meant to allow you to explore how the silicate weathering thermostat worked in earth's past, when the sun was a lot less intense than it is today. However, this part of the model is not working now.

After you run `run_geocarb`, you would read the data in with `read_geocarb(filename)`. This function will return a data frame with the columns `year`, `co2_total`, `co2_atmos`, `alkalinity_ocean`, `delta_13C_ocean`, `delta_13C_atmos`, `carbonate_ocean`, `carbonate_weathering`, `silicate_weathering`, `total_weathering`, `carbon_burial`, `degassing_rate`, `temp_atmos`, and `temp_ocean`.

Refresher on Plotting Several Variables

You may want to go back to the documentation for Lab #2 and refresh your memory about the `pivot_longer()` function for manipulating data frames and tibbles, and the different ways we can use `ggplot` to plot several variables on the same plot.

Suppose you have a tibble with columns `time`, `foo` and `bar`, as shown below:

```
df = tibble(time = seq(100), foo = -1 + 0.1 * time - 0.001 * time^2,
            bar = sin(time / 10))
kable(head(df), digits = 2)
```

time	foo	bar
1	-0.90	0.10
2	-0.80	0.20
3	-0.71	0.30
4	-0.62	0.39
5	-0.52	0.48
6	-0.44	0.56

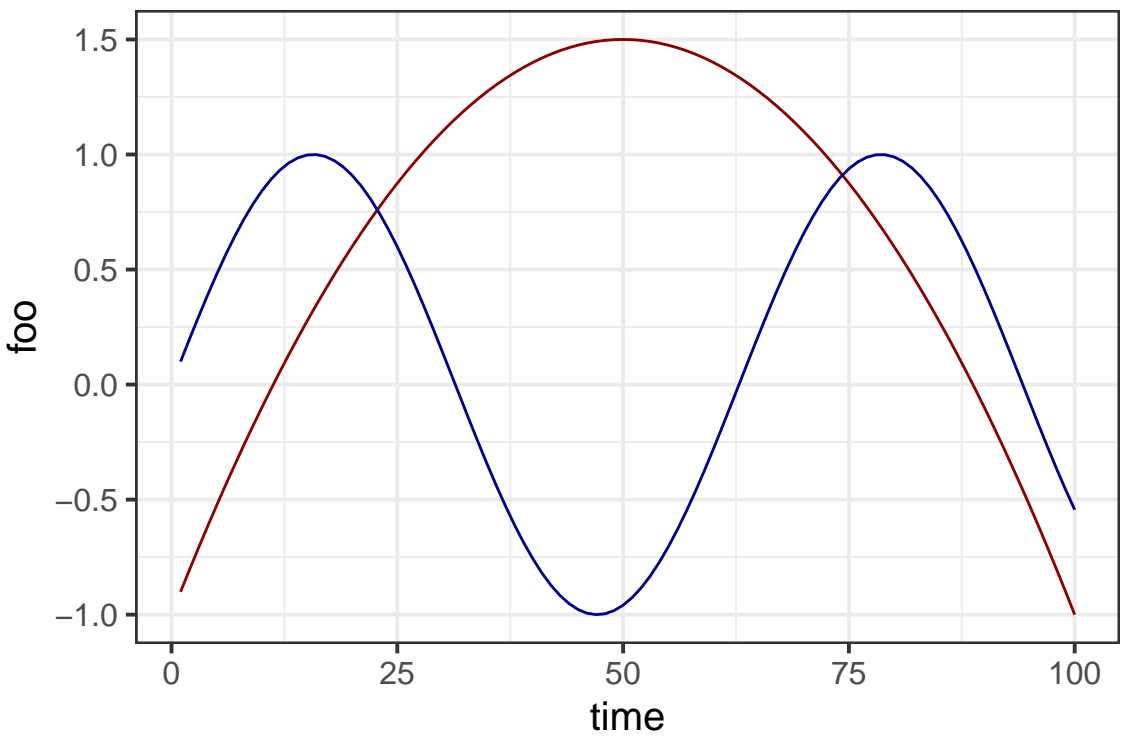

Now, suppose you want to plot `foo` and `bar` on the same graph. You can do

```
ggplot(df, aes(x = time)) + geom_line(aes(y = foo), color = "darkred") +
  geom_line(aes(y = bar), color = "darkblue")
```

But it is more elegant to write

```
df_tidy = pivot_longer(df, cols = -time, names_to = "variable",
                       values_to = "value")
kable(head(df_tidy))
```

time	variable	value
1	foo	-0.9010000
1	bar	0.0998334
2	foo	-0.8040000

time	variable	value
2	bar	0.1986693
3	foo	-0.7090000
3	bar	0.2955202

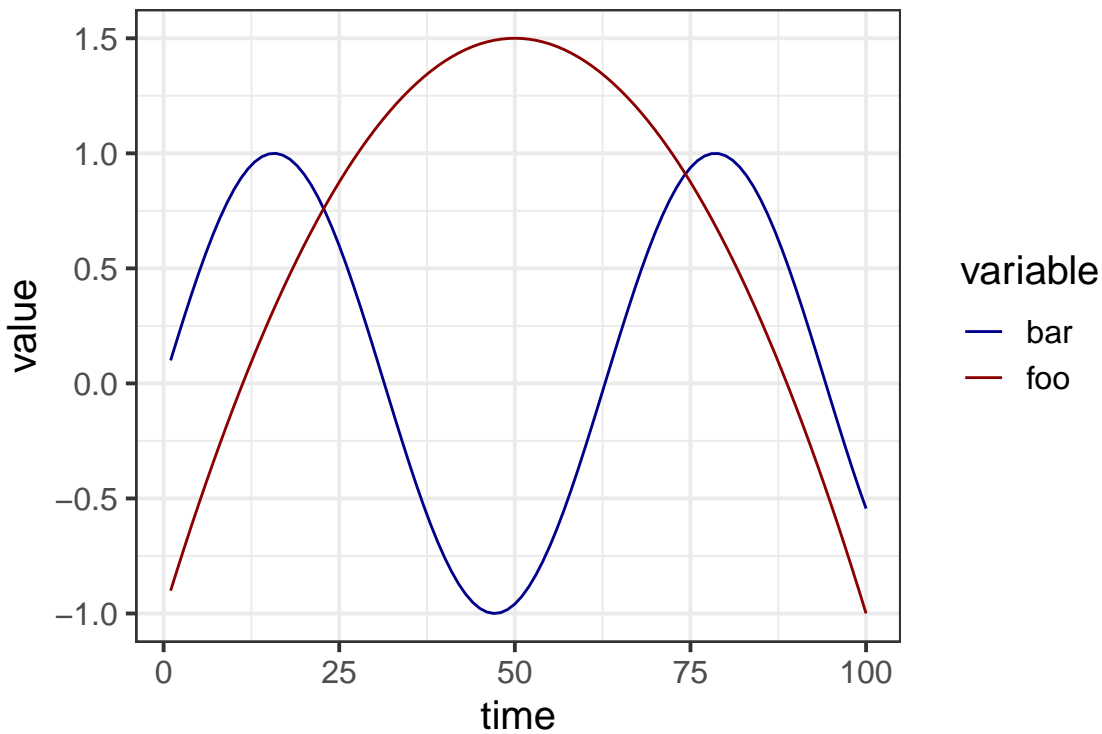

Now you can plot this:

```
ggplot(df_tidy, aes(x = time, y = value, color = variable)) + geom_line() +
         scale_color_manual(values = c(foo = "darkred", bar = "darkblue"))
```

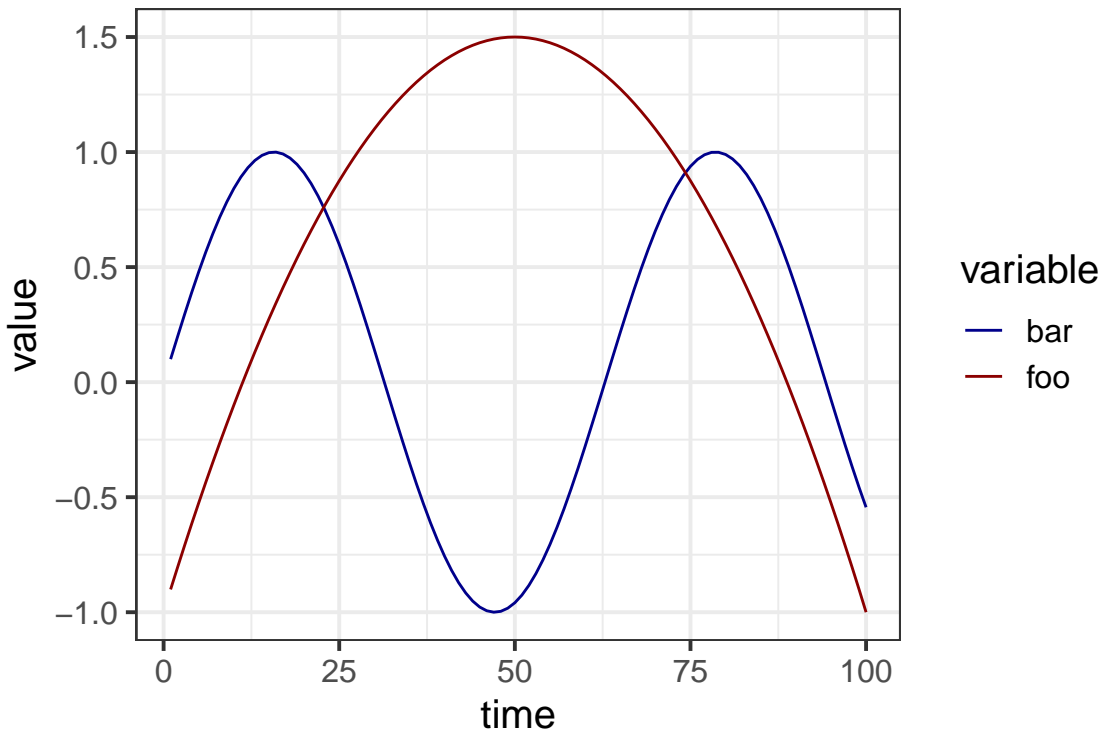

And you can put this all together in a single expression using pipes:

```
pivot_longer(df, cols = -time, names_to = "variable",
             values_to = "value") %>%
  ggplot(aes(x = time, y = value, color = variable)) + geom_line() +
  scale_color_manual(values = c(foo = "darkred", bar = "darkblue"))
```

Modifying the Axes of a Plot

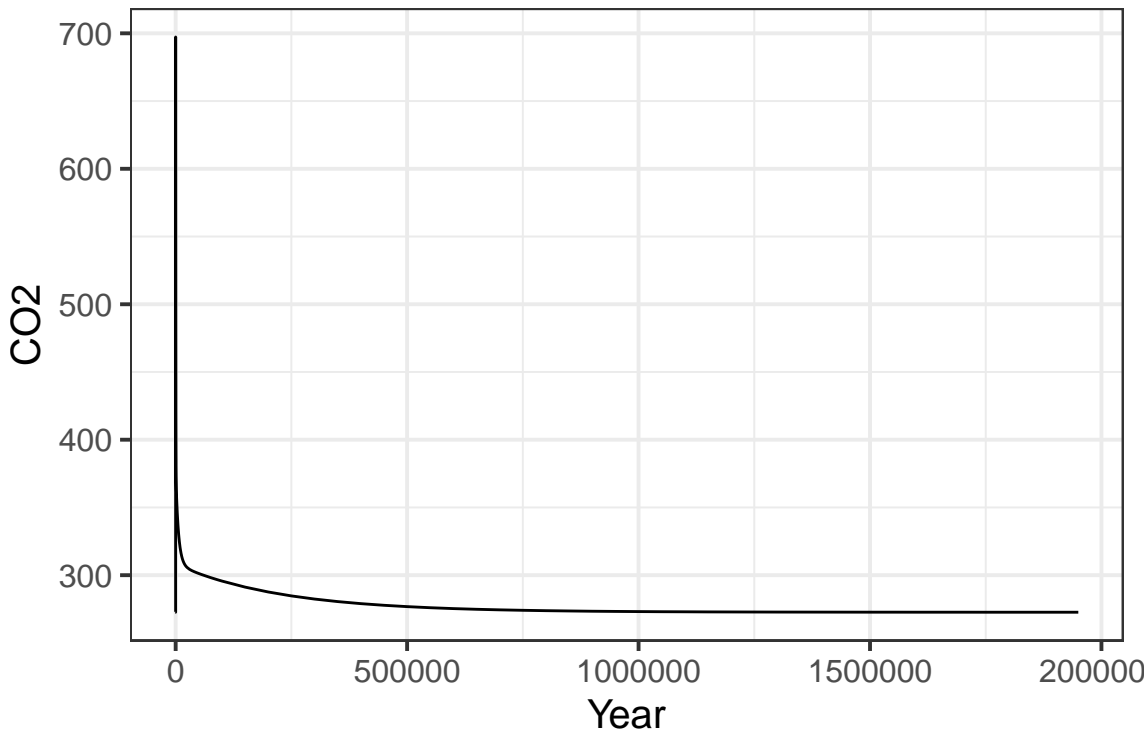

Sometimes you have a lot of data and you just want to plot a small part of it. Consider the following GEOCARB model run:

```
geocarb_data = run_geocarb(1000)
ggplot(geocarb_data, aes(x = year, y = co2_atmos)) + geom_line() +
  labs(x = "Year", y = "CO2")
```

This shows us all 2 million years of the model run, but we can't see the detail of what's happening near year zero. There are several ways we can zoom our plot in to look only at the region near year zero:

1.

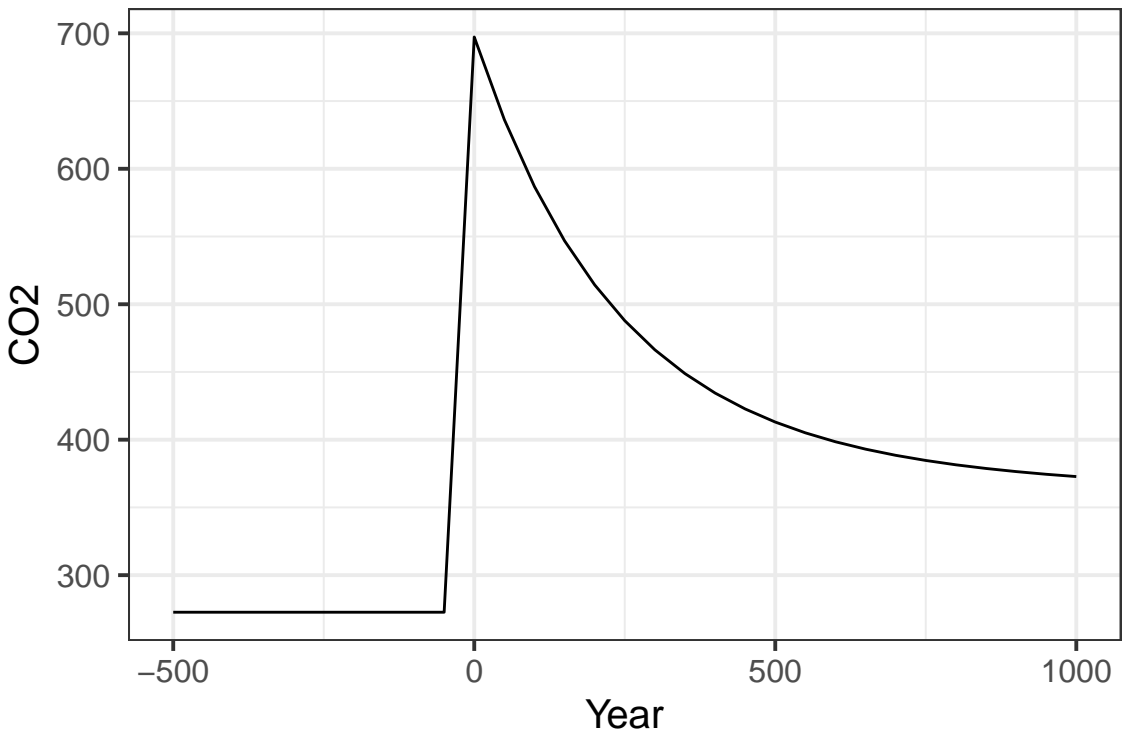

Use the `xlim` and `ylim` functions to set limits:

```
ggplot(geocarb_data, aes(x = year, y = co2_atmos)) + geom_line() +
  xlim(-500, 1000) + labs(x = "Year", y = "CO2")
```

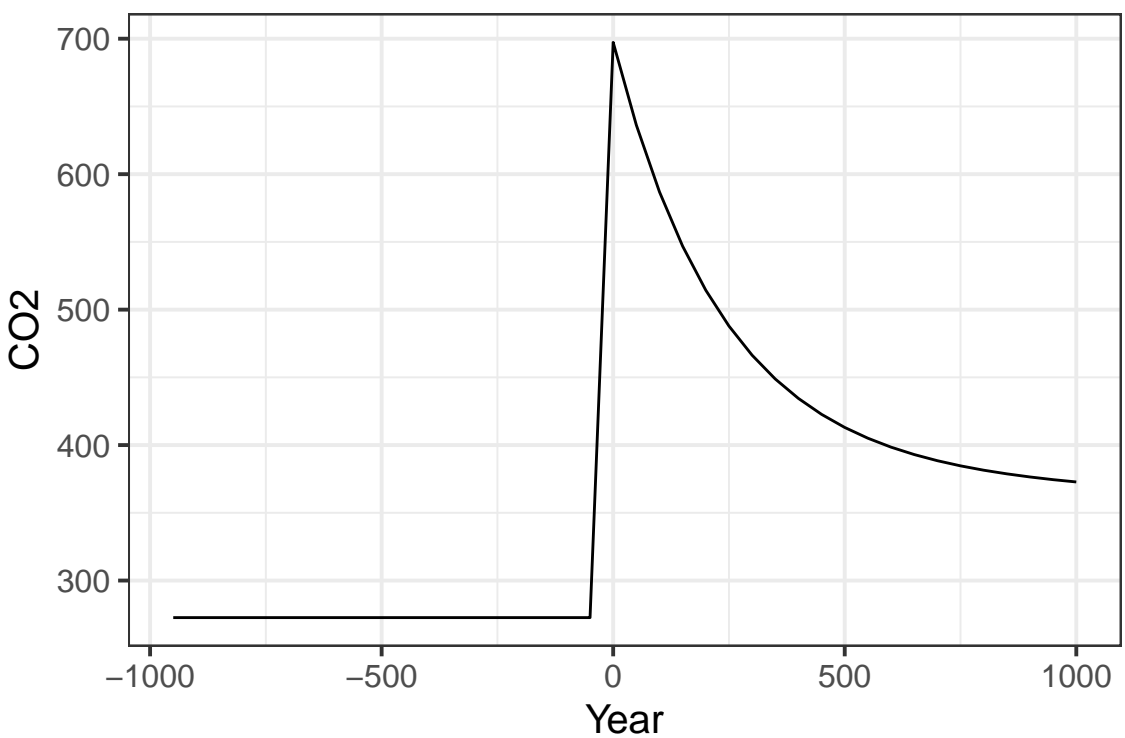

If you only want to change one limit, and leave the other at its default, you can put `NA` for the limit you want to leave alone:

```
ggplot(geocarb_data, aes(x = year, y = co2_atmos)) + geom_line() +
  xlim(NA, 1000) + labs(x = "Year", y = "CO2")
```

2. Use the `scale_x_continuous` and `scale_y_continuous` functions

```
ggplot(geocarb_data, aes(x = year, y = co2_atmos)) + geom_line() +
  scale_x_continuous(limits = c(NA, 1E4), labels = label_comma()) +
  labs(x = "Year", y = "CO2")
```

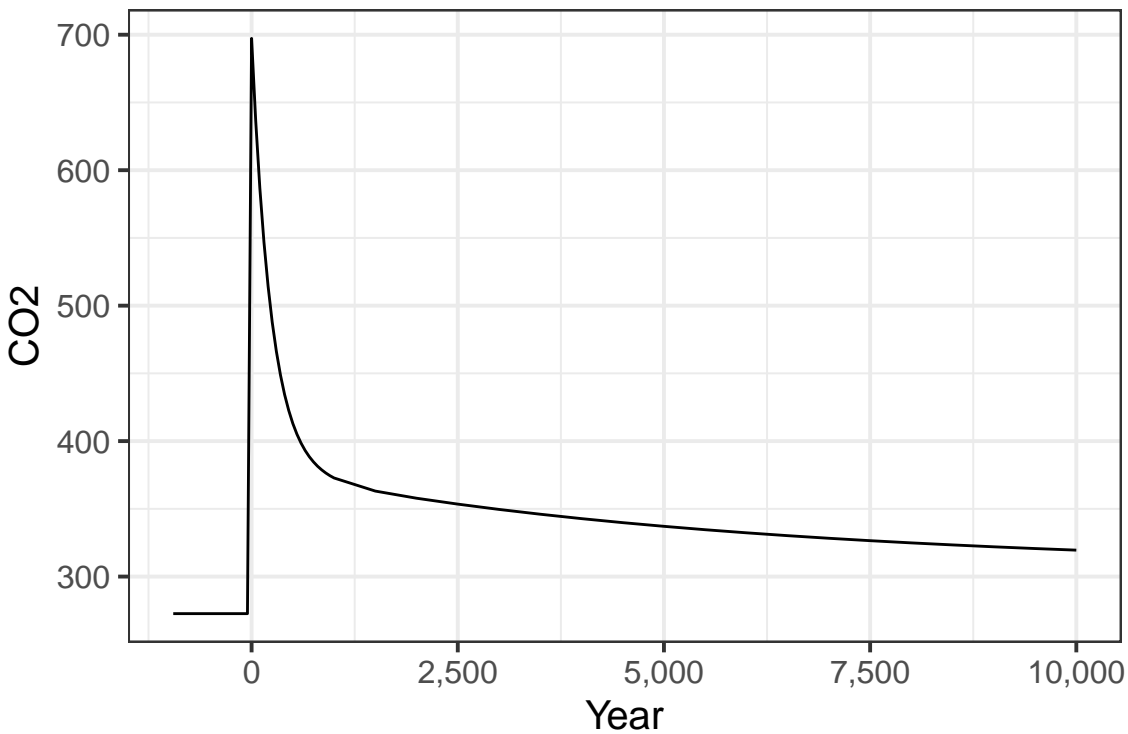

Using the `scale_x_continuous` and `scale_y_continuous` functions lets you also modify the way numbers are formatted on the axis. Here, I used the `label_comma()` function to insert commas in the thousands and millions places. Other label commands include `label_percent`. You can read more about these at the web page for the `scales` package.

3. Another approach to limiting the extent of the plot is to filter the data before you call `ggplot`

```
geocarb_data %>% filter(year >= -500, year <= 1000) %>%
  ggplot(aes(x = year, y = co2_atmos)) + geom_line() +
  labs(x = "Year", y = "CO2")
```

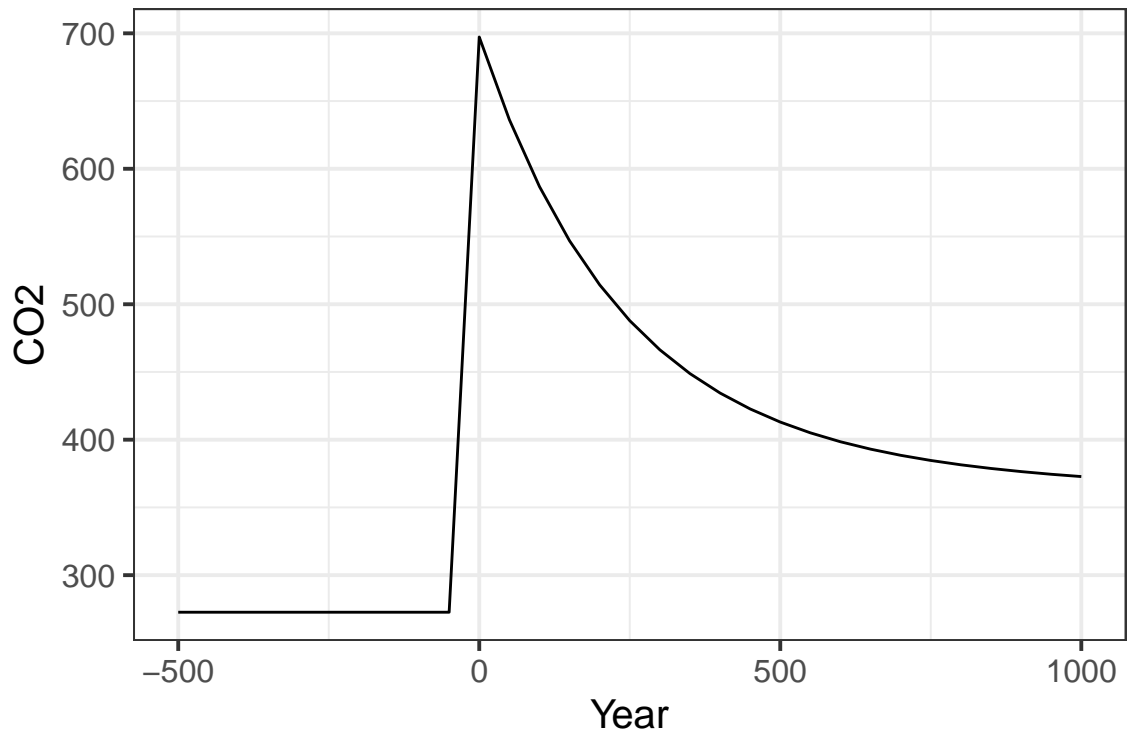

Exercises for Lab #6

Exercise 1: Weathering as a Function of CO_2

In the steady state, the rate of weathering must balance the rate of CO_2 degassing from the Earth, from volcanoes and deep-sea vents.

Write this exercise up as a discussion of what happens when the rate of volcanic degassing changes. This rate has changed many times in Earth's history.

- Discuss how CO_2 and temperature change both in the first thousand years after the rate of degassing changes, and also in the longer term, over the course of one or two million years.
- Discuss what causes the amount of CO_2 in the atmosphere to stabilize after the degassing rate changes.
- Discuss how the size of the change in degassing rage affects the amount of change in CO_2 and temperature between the original climate and where they finally stabilize with the new degassing rate.
- Explain the role of the silicate weathering thermostat in stabilizing the amount of CO_2, and what determines the final stable value of CO_2.

Details:

Run a simulation with `co2_spike` set to zero, and set the model to increase the degassing rate at time zero (i.e., set `degas_sim` to a higher value than `degas_spinup`). Leave `degas_spinup` at

7.5 and start out by setting `degas_sim = 10`.

a) Does an increase in CO_2 degassing drive atmospheric CO_2 up or down? How long does it take for CO_2 to stabilize after the degassing increases at time zero?

   For the purposes of this exercise, consider that CO_2 has stabilized when the rate of change in `co2_atmos` for a time-step in the model is less 2×10^{-5} ppm per year.

   Hint: Look back to the discussion of the `lag()` function in Lab #2. The expression `co2_atmos - lag(co2_atmos)` will tell you the change in `co2_atmos` from the previous row to the current one in a tibble or data frame, and the expression `year - lag(year)` will tell you the number of years that passed from the previous row to the current one. Then `(co2_atmos - lag(co2_atmos)) / (year - lag(year))` will tell you the rate of change of CO_2, in ppm per year.

   If you have a tibble of data from a GEOCARB run, you can use the `mutate` function to add a new column to your tibble, and then use the `filter` function to select only the rows where `year > 0` (so you're looking after the change in degassing) and where the rate of change of CO_2 is less than 2×10^{-5} ppm per year. Remember that in R, you would write 2×10^{-5} as `2E-5` or `2.0E-5`.

b) Check that the model balances silicate weathering against CO_2 degassing when the CO_2 in the atmosphere stabilizes. Use `ggplot` to make a graph illustrating this balance. What is causing the silicate weathering rate to change?

   Hint: This is a good place to use the `pivot_longer` function to make a plot with two different variables, as I described above.

c) Repeat this run with a range of degassing values for the simulation phase and make a table or a graph of the equilibrium CO_2 concentration versus the degassing rate.

   Does the weathering rate always balance the degassing rate when the CO_2 concentration stabilizes?

d) Take the last row from each of the the simulations you ran in part (c). This gives the values of all the variables 1.95 million years after the simulation began. Combine these into a single data frame, or tibble, and plot the silicate weathering rate versus the atmospheric CO_2 concentration. What does the relationship look like?

e) Take the same data you used in part (d) and plot the silicate weathering rate versus the atmospheric temperature.

   What does this relationship look like?

Exercise 2: The long-term fate of fossil fuel CO_2

Write this exercise up as a discussion of what happens if 2000 billion tons of carbon is released into the atmosphere as CO_2. What do you learn from GEOCARB about where that CO_2 ends up and how the earth removes it from the atmosphere. Discuss how long the removal takes and what the implications are for how we should think about CO_2 in comparison to other kinds of pollution.

Details

Use the GEOCARB model in its default configuration.

a) Run the model with no CO_2 spike at the transition. What happens to the weathering rates (Silicate, Carbonate, and Total) at the transition from spinup to simulation (i.e., year zero)?

   This is not a trick question. The answer should be obvious and simple.

b) Now set the CO_2 spike at the transition to 2000 (2000 billion tons of carbon).

   - What happens to the weathering at the transition? How does weathering change over time after the transition?
   - How long does it take for CO_2 to roughly stabilize (stop changing)?

c) In the experiment from (b), how do the rates of total weathering and carbonate burial change over time?

   - Plot what happens from shortly before the transition until 10,000 years afterward.
     Hint: See the discussion at the beginning of the lab instructions where I describe how to plot only a certain range of the data.
   - Now plot the carbon burial and total weathering for the range 1 million years to 2 million years. How do the two rates compare?

Exercise 3 (Graduate Students Only): How the Land Plants Changed the Carbon Cycle

The roots of plants accelerate weathering by two processes: First, as they grow, they open up the soil, making it more permeable to air and water. Second, the roots pump CO_2 down into the soil.

Write this exercise up as a report on the effects plants have on atmospheric CO_2 concentrations. If you turn off the plants during the spinup and then turn them on during the simulation, this simulates vascular land plants (plants with roots, stems, etc.) suddenly appearing in a world where they did not previously exist. How would this have affected the global carbon cycle and the composition of the atmosphere?

Details

Run a simulation with no CO_2 spike at the transition and with no plants in the spinup, but with plants present in the simulation.

a) What happens to the rate of weathering when plants are introduced in year zero? Does it go up or down right after the transition? WHat happens later on?

b) What happens to atmospheric CO_2, and why?

c) When the CO_2 concentration changes, where does the carbon go?