Take a card from the questions group and make the equation that goes with it.

1	1	2
2	3	3
4	4	5

5	6	6
7	7	8
8	9	9

−

+

=

Chase has 4 dogs and Marshall gives him 4 more. How many does he have now?

Vader had 10 spaceships but 2 fell into a black hole. How many does he have left?

Jane had 1 vet set at home and then she got 2 more for her birthday. How many does she have now in all?

Jordi buys 10 candy canes and then he gives 3 to a friend. How many does Jordi have now?

There were 5 kids swimming in the pool. Then 3 more kids got in the pool. How many kids are in the pool in all?

Jon has 10 black cars, but he loses 2. How many does he have now?

Michael has baked 6 cookies but he needs 10 so he can invite all his friends. How many more does he need to bake?

There are 3 boats on the water, and then 2 more boats come. How many boats are there in all?

There were 10 mini pizzas on the plate and then the dog ate 8. How many are there left?

Justin had 10 pairs of shoes, and he gave 3 to his brother. How many does Justin have now?

Emma has 8 crayons but she needs 10 to color her picture. How many more crayons does she need?

Michael brought 5 balloons to the party. Then Jon brought 4 balloons. How many do they have in all?

Luke had 7 magic hats and then he left 3 on the plane. How many does he have now?

The baby had 1 pair of shoes and his parents forgot the 1 pair on the plane. How many does he have now?

There were 10 candles on the cake and 0 were added. How many candles are there on the cake?

There were 9 chairs in the room and 0 were taken out. How many chairs are there?