Name: _____ Date: _____

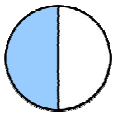

$\frac{1}{2}$

Math Worksheets

Fractions Worksheet

Circle the correct answer in each section. The first one is done for you.

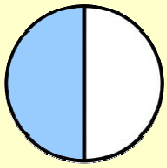

$\frac{1}{2}$ $\frac{1}{3}$ $\frac{1}{4}$

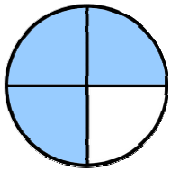

$\frac{2}{3}$ $\frac{3}{5}$ $\frac{3}{4}$

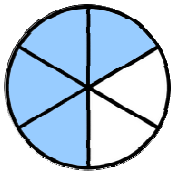

$\frac{4}{5}$ $\frac{4}{6}$ $\frac{3}{6}$

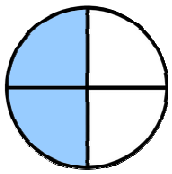

$\frac{2}{4}$ $\frac{3}{4}$ $\frac{2}{5}$

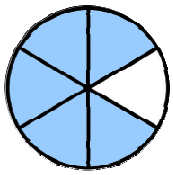

$\frac{4}{6}$ $\frac{5}{6}$ $\frac{5}{8}$

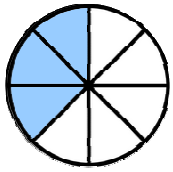

$\frac{2}{8}$ $\frac{3}{8}$ $\frac{3}{6}$

Math Worksheets | © Copyright KidsLearningStation.com | www.kidslearningstation.com