LAB4

Student Name -Harsh Rathod
Student ID -202201212

Q.1

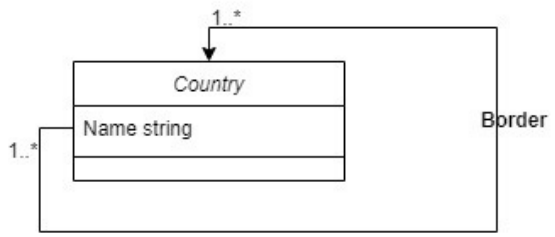

Prepare a class diagram for the following object diagram that shows a portion of Europe. Q1

Q.2 Prepare a class diagram for object diagram given in Figure -2. Explain your multiplicity decisions.What is the smallest number of points required to construct a polygon? Does it make a difference. whether or not point may be shared between polygons? Your answer should address the fact that points are ordered.

Q2

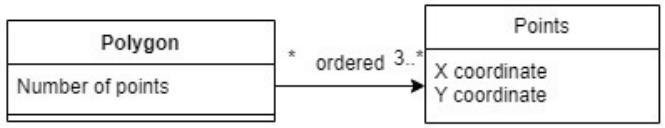

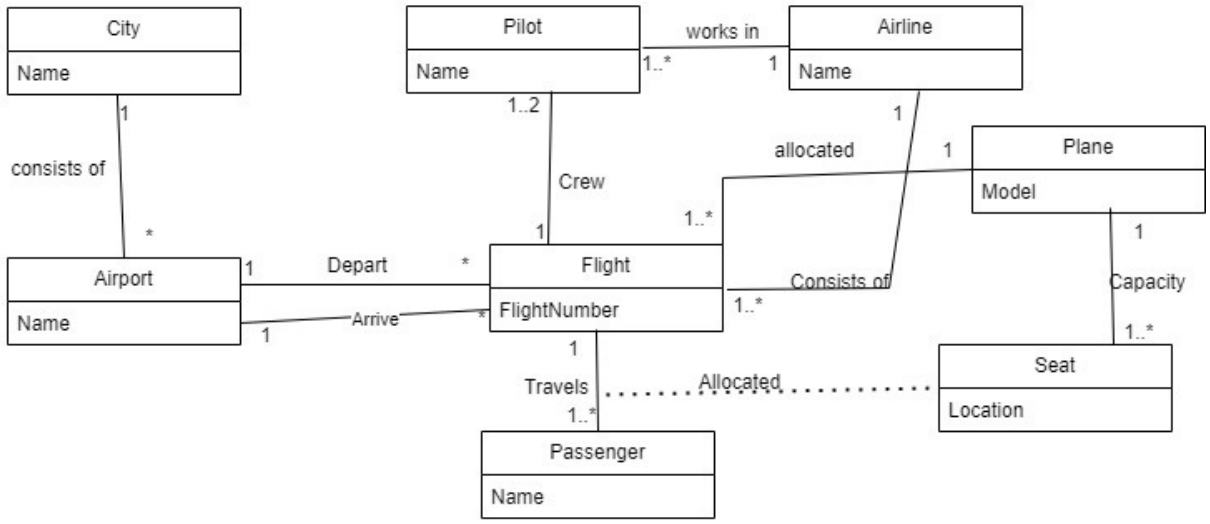

Figure 3 is a partially completed class diagram of an air transportation system. Add multiplicities in the diagram. Also add association names to unlevelled associations.

Q.4

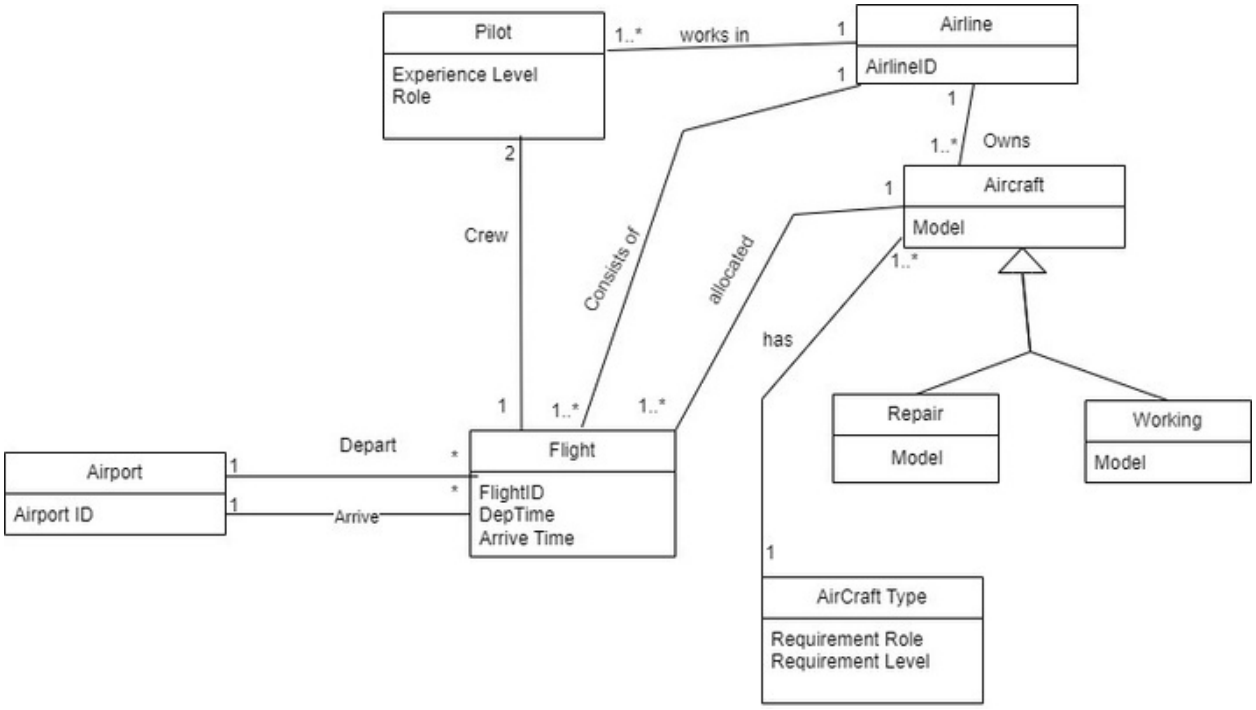

We want to model a system for management of flights and pilots. An airline operates flights. Each airline has an ID. Each flight has an ID a departure airport and an arrival airport: an airport as a unique identifier. Each flight has a pilot and a co-pilot, and it uses an aircraft of a certain type; a flight has also a departure time and an arrival time. An airline owns a set of aircrafts of different types. An aircraft can be in a working state or it can be under repair. In a particular moment an aircraft can be landed or airborne. A company has a set of pilots: each pilot has an experience level: 1 is minimum, 3 is maximum. A type of aeroplane may need a particular number of pilots, with a different role (e.g.: captain, co-pilot, navigator): there must be at least one captain and one co-pilot, and a captain must have a level 3.

Pilot
Experience Level
Role
1..*
works in
1
Airline
AirlineID
1
1
1..*
Owns
1
Aircraft
Model
2
Crew
Consists of
allocated
1..*
has
1
1..*
1..*
Repair
Model
Working
Model
Depart
*
Flight
Airport
1
*
FlightID
DepTime
Arrive Time
Airport ID
1
Arrive
1
AirCraft Type
Requirement Role
Requirement Level