# PA9 Part 1

1)

1) [24]

2) [24 | 60]

3) [24 | 60 | 100]

4)

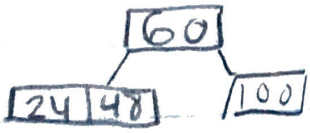


5)

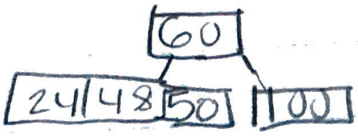


17 6)

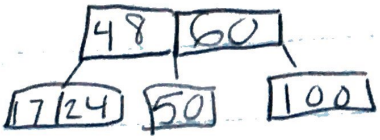


2 7)

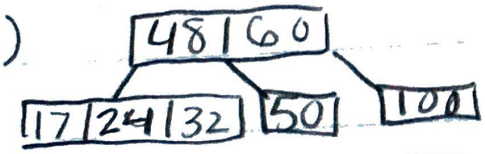


4 8)

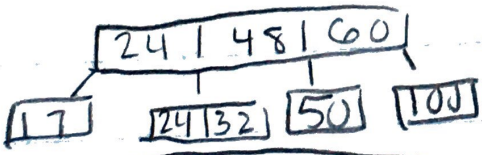


9)

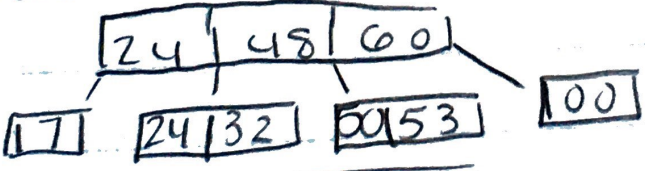


78 10)

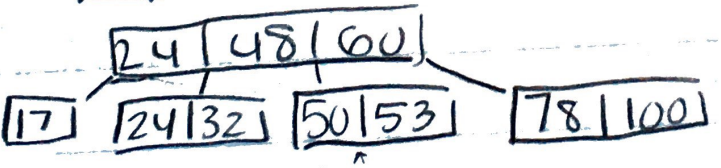


103 11)

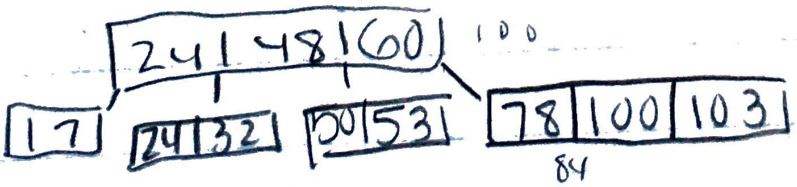


84 12)

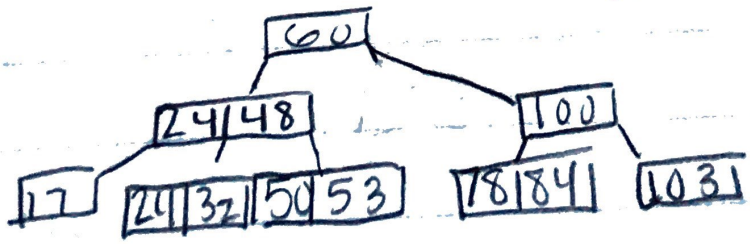


24 13)

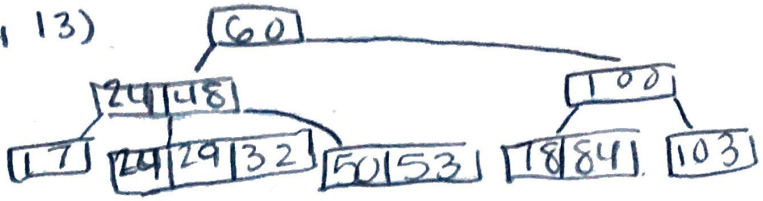


87 14)

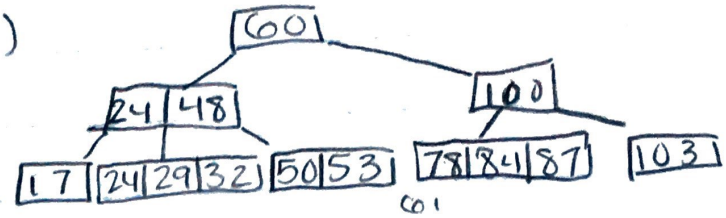


61 15)

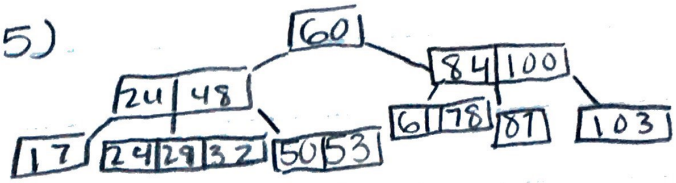

2) Graph Search.

1) {(0,3), (0,4), (0,6), (4,1), (4,2), (1,8), (8,9), (6,5), (5,

a)

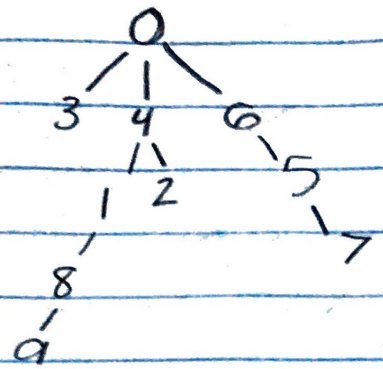


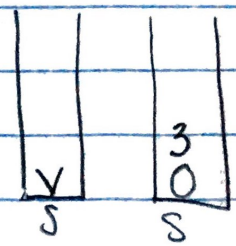


b) 0 3 4 6 1 2 5 8 7 9 U=V

c) 0 6 5 7 4 2 1 8 9 3

2) {(1,3), (1,6), (1,8), (2,5), (2,7), (3,5), (4,7), (6,9), (8,9)}

a)

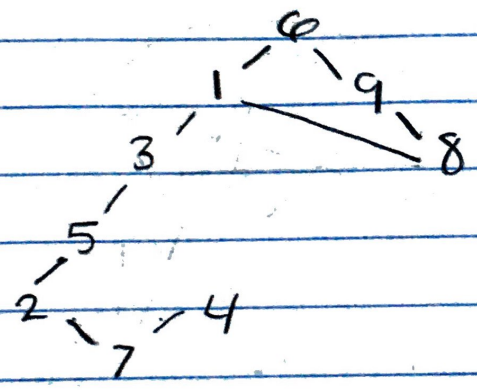


b) 8 1 9 3 6 5 2 7 4

c) 6 9 8 1 3 5 2 7 4