Assignment 4: Binary Trees

Harrison Maksimik

2023/11/26

1. Draw an expression tree corresponding to each of the following

   (a)

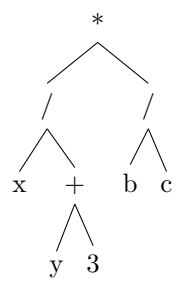

Inorder traversal is: x / y + 3 * b / c

   (b)

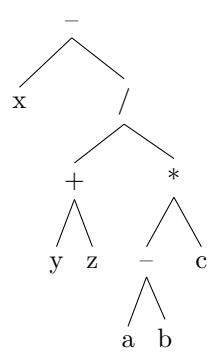

Postorder traversal is: x y z + a b − c * / −

   (c)

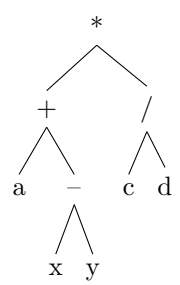

Preorder traversal is: * + a − x y / c d

2.

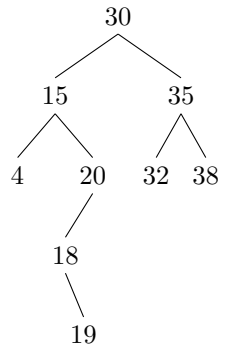

Considered the output of a `to_string` method below and show the tree that would be built by the following data lines is the binary search tree