By submitting this exam I affirm I have read and complied with all instructions and requirements herein.

Isaiah Vogt

Name *(required)*

885972638

CWID *(required)*

A. Graph Set A

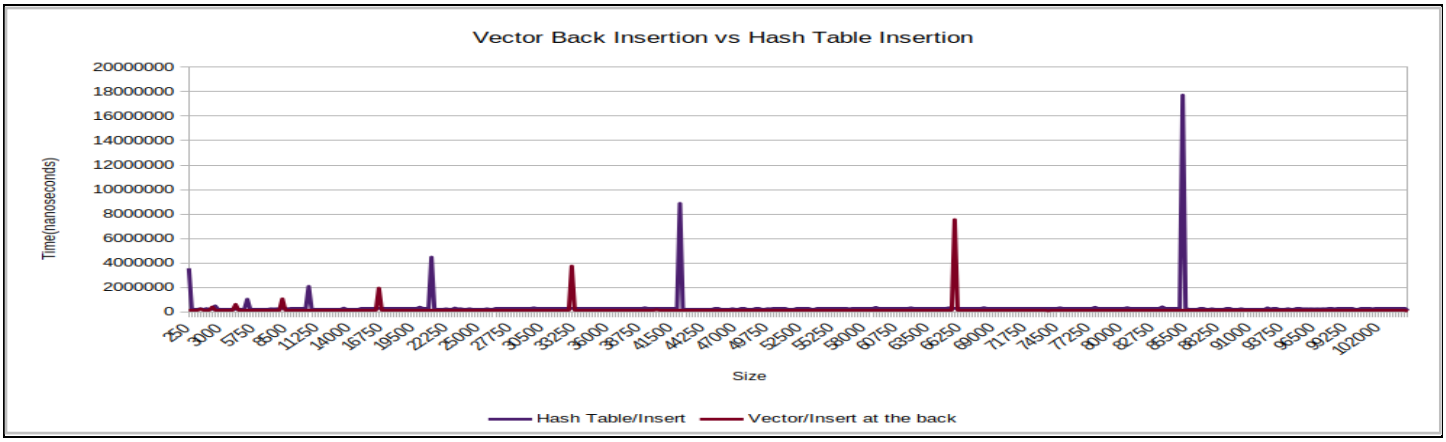

Figure A-1: **Vector Outperforms Hash in Capacity Doubling**

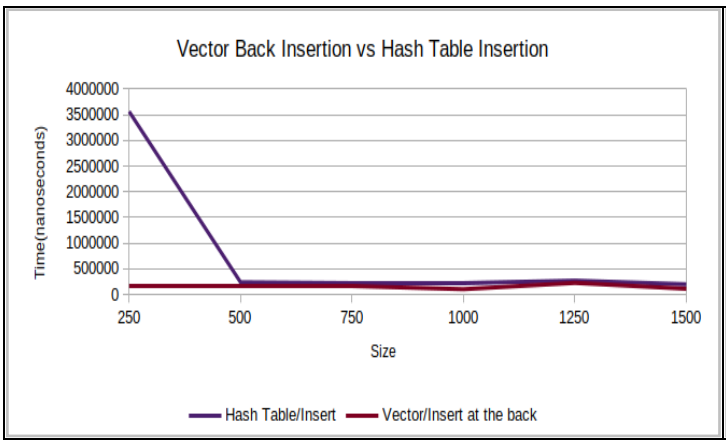

Figure A-2: **Vector Construction More Efficient than Hash**

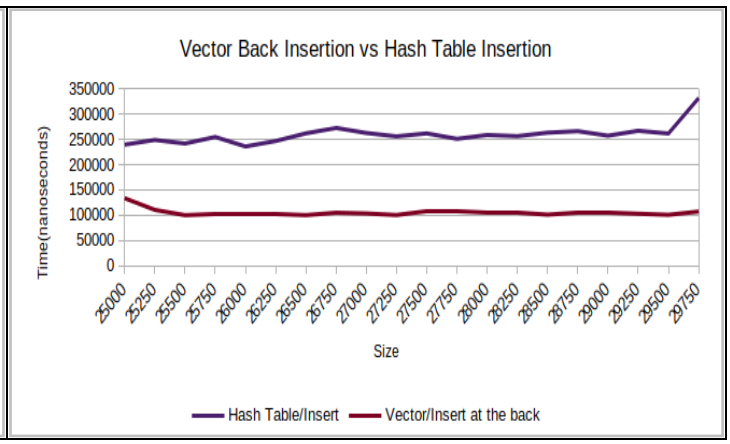

Figure A-3: **Amortized Vector Insertion Outperforms Hash**

B. Graph Set B

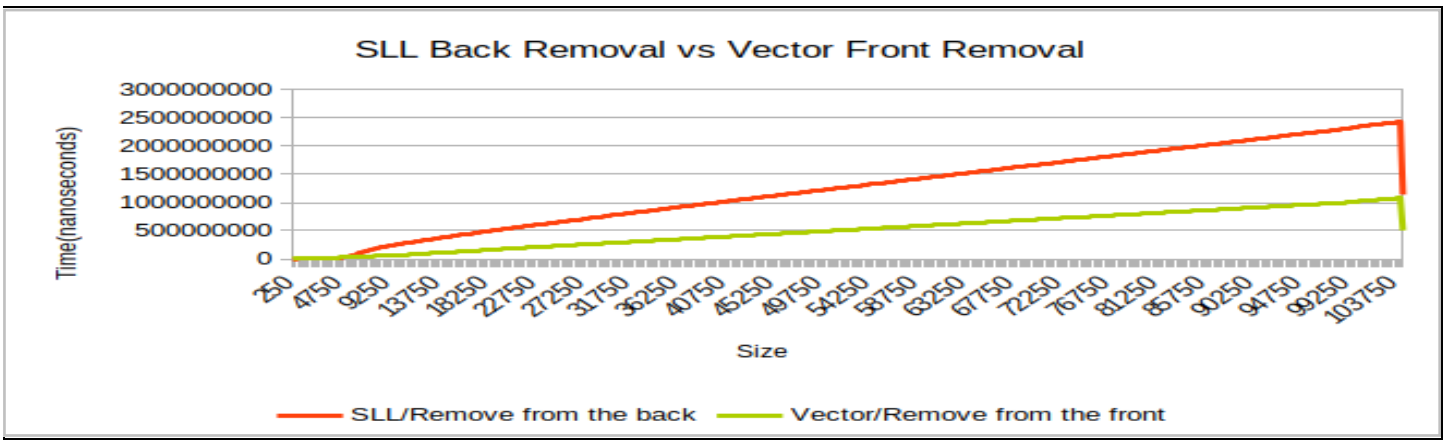

Figure B-1: **Vector Move Handling Outpaces SLL Traversal**

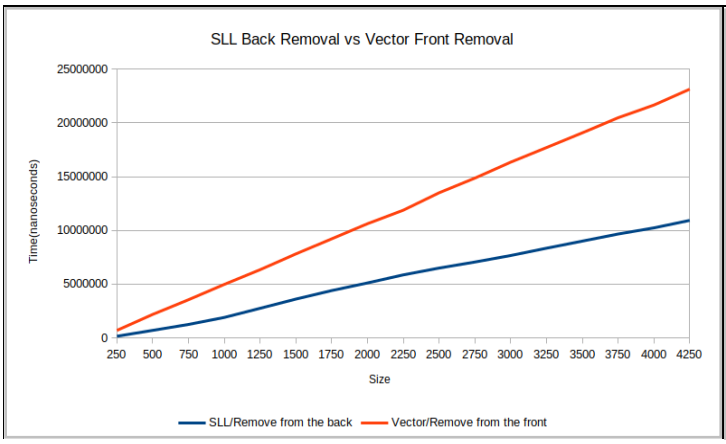

Figure B-2: **SLL Traversal Outpaces Vector for Smaller Sizes**

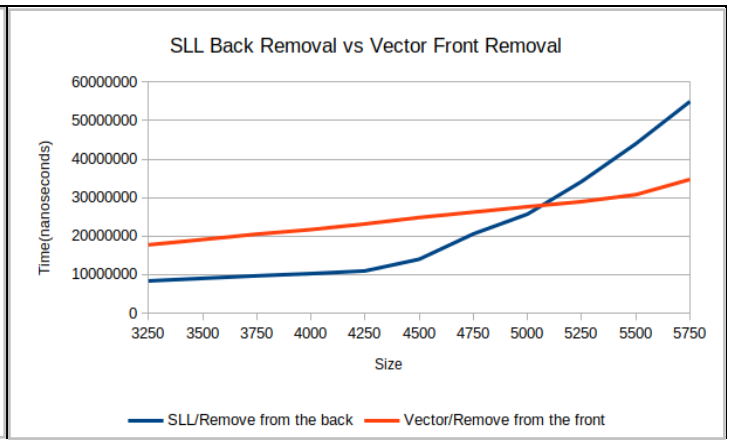

Figure B-3: **Vector Removal More Viable at Sizes > 5000**

C. Graph Set C

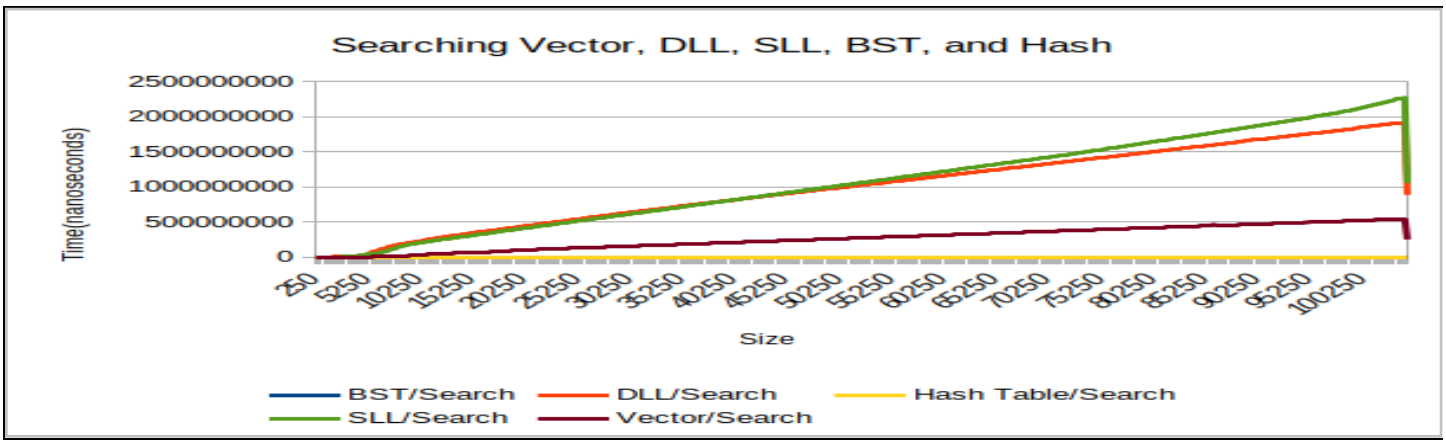

Figure C-1: **Hash and BST Search Outpace Iterative Search**

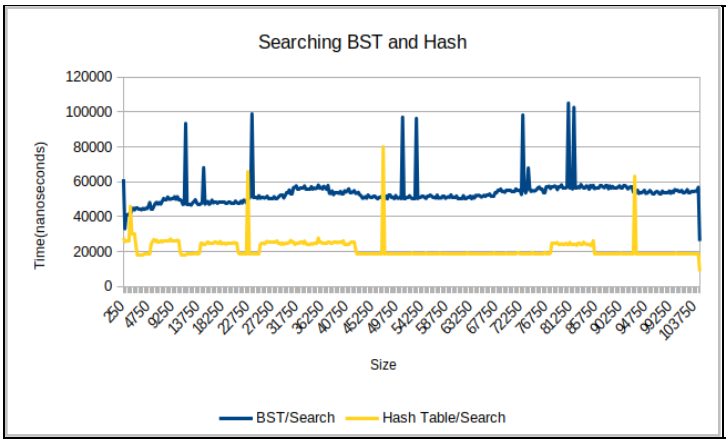

Figure C-2: **Large Collisions are less freq than BST balancing**

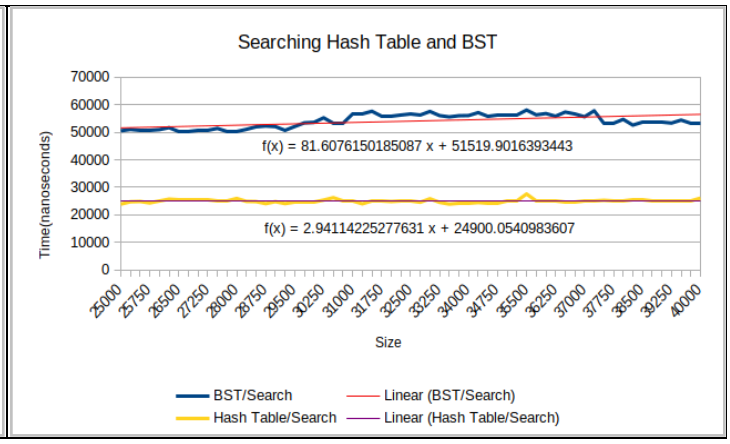

Figure C-3: **Constant Hash Search Outpaces BST Log Search**

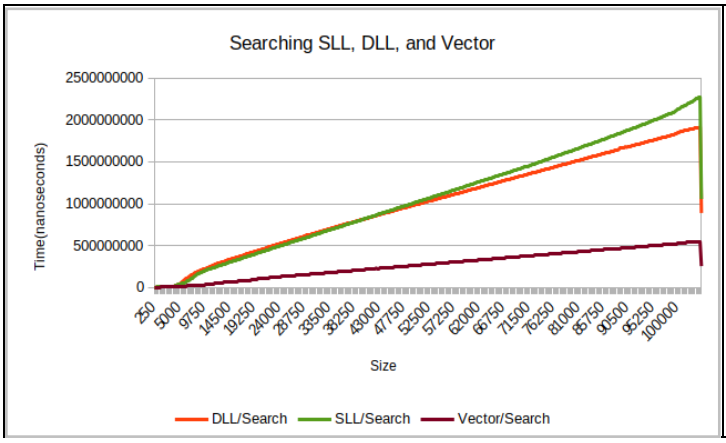

Figure C-4: **Vector Contiguous Memory Beats Node Traversal**

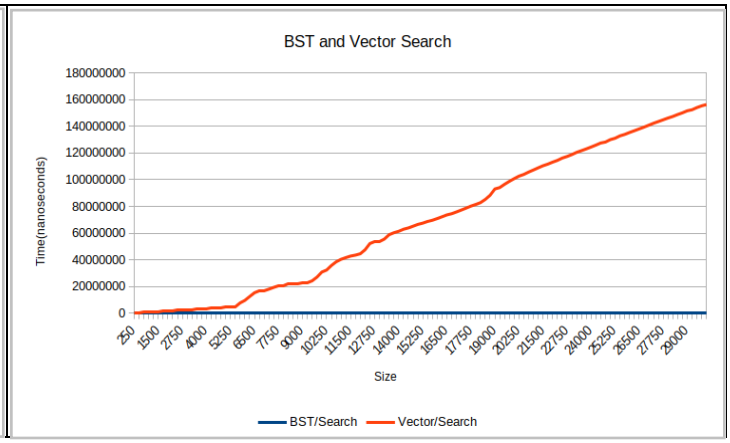

Figure C-5: **Log BST Search Outpaces Constant Vect. Search**

D. Graph Set D

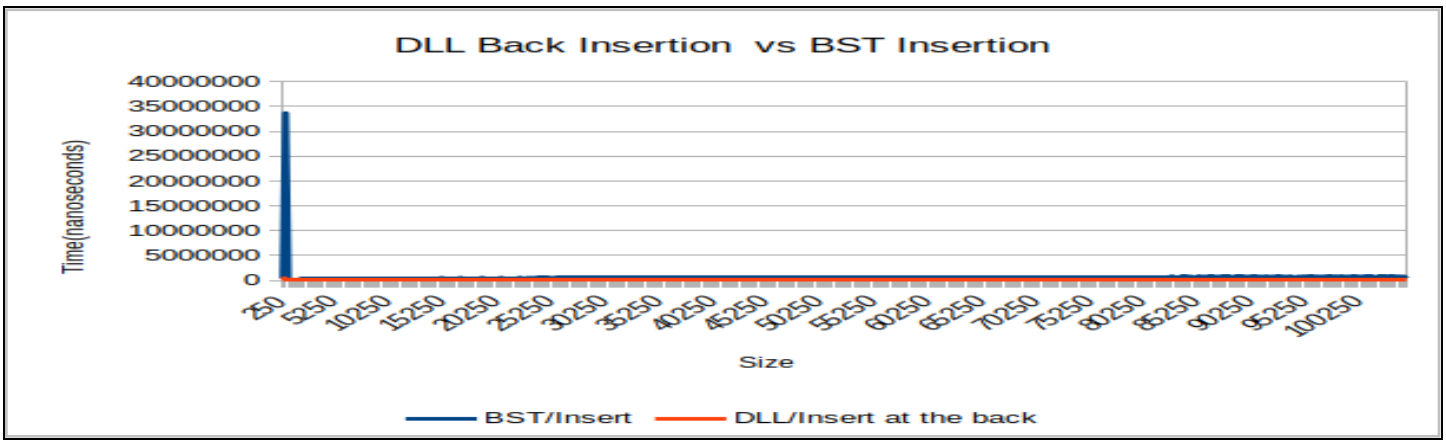

Figure D-1: **DLL Insertion vs. BST w/ Balancing Outlier**

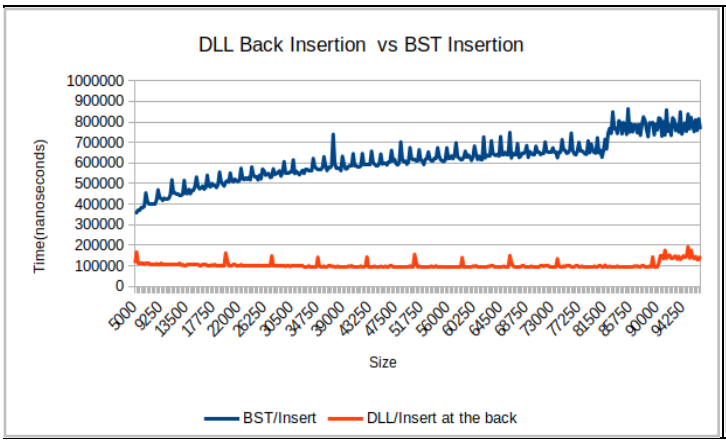

Figure D-2: **DLL Constant Insertion Beats BST Log Insertion**

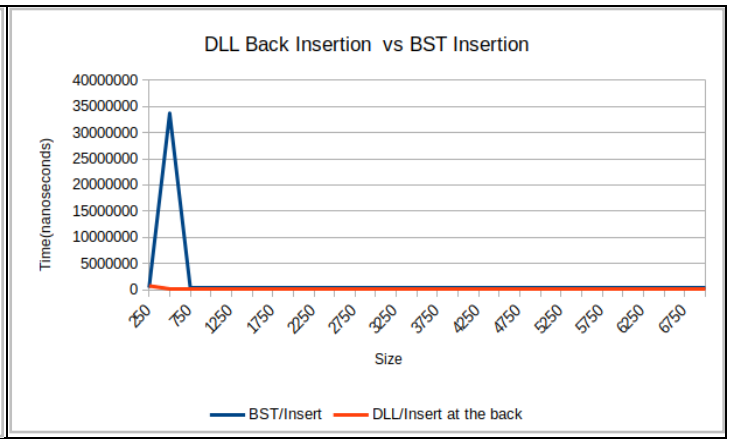

Figure D-3: **Early BST Balancing Skews Average Complexity**

E. Graph Set E

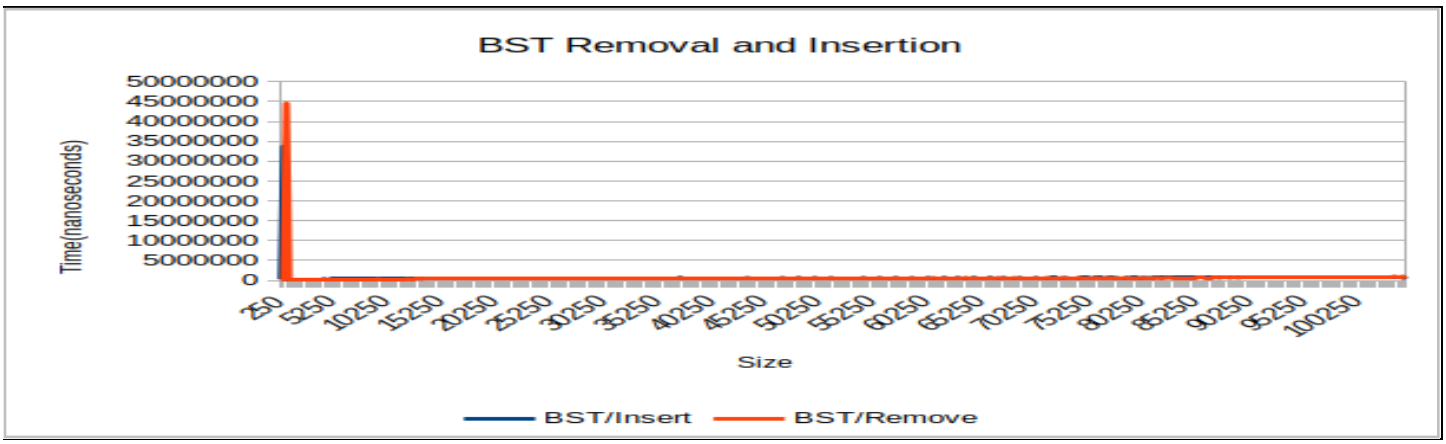

Figure E-1: **Similar Complexity in BST Removals/Insertions**

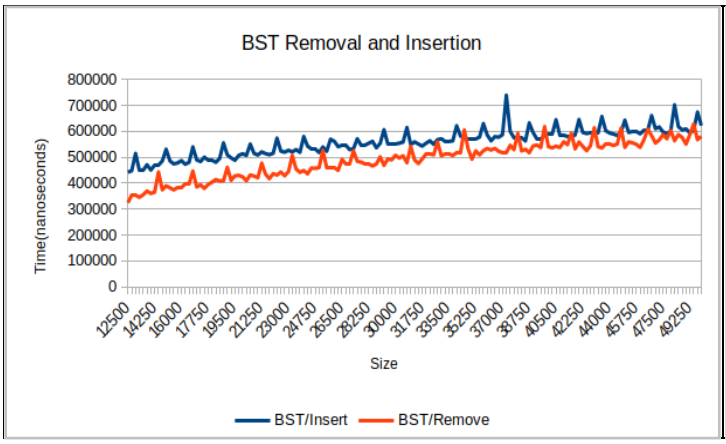

Figure E-2: **Congruent Balancing in BST Insertion/Remove**

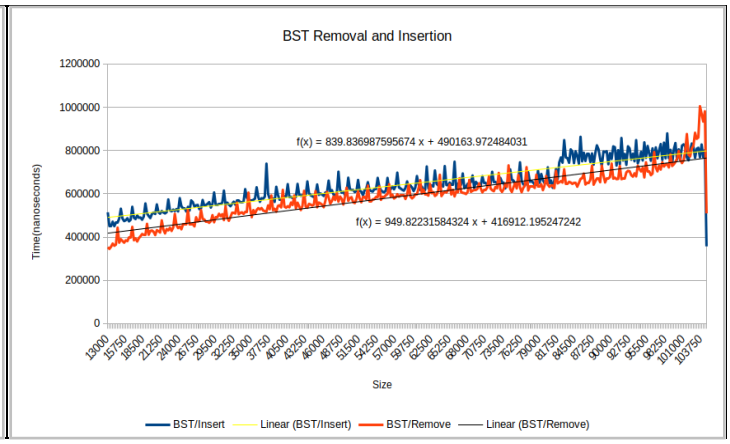

Figure E-3: **Analogous Log. Slopes for Insertion/Remove**