Nombre: _____

El PROFE

EJERCICIOS DE RESTA

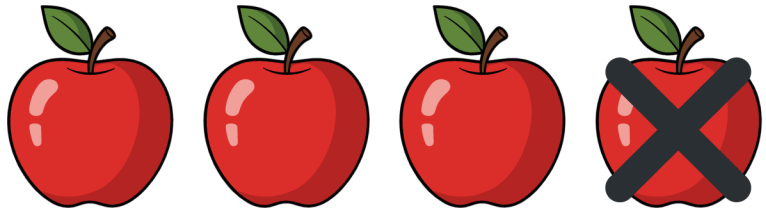

4 - 1 = 3

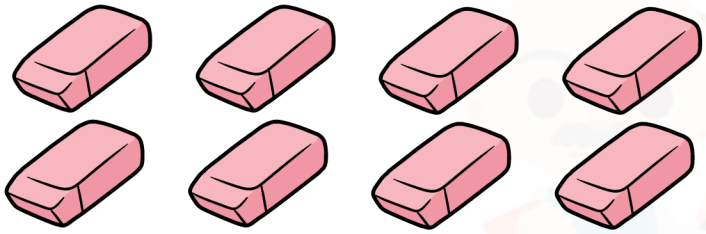

8 - 4 = ☐

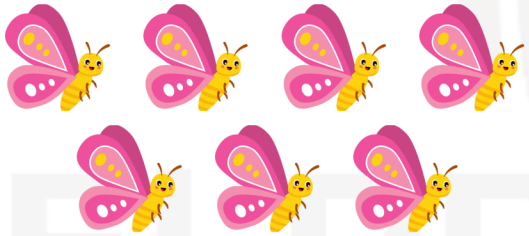

7 - 3 = ☐

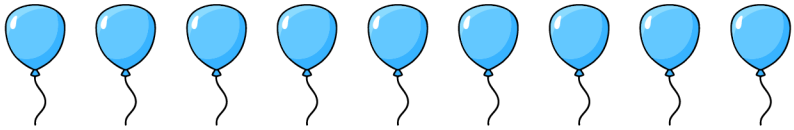

9 - 5 = ☐

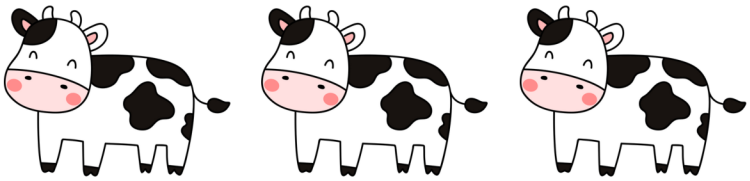

3 - 2 = ☐

Nombre: _____

El PROFE

EJERCICIOS DE RESTA

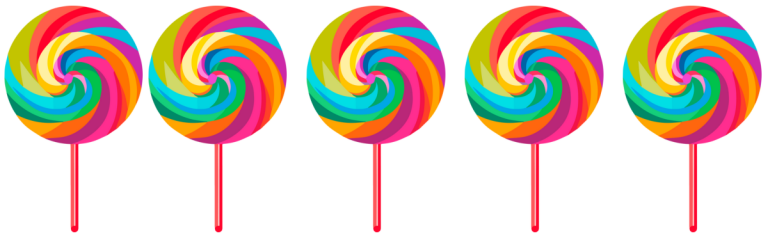

5 - 2 = ☐

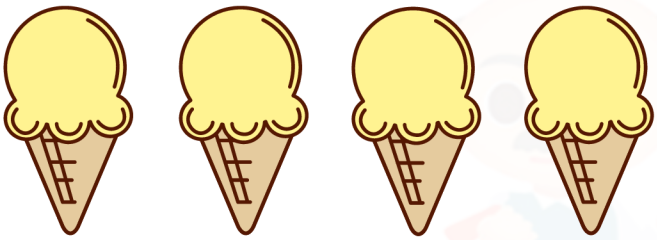

4 - 3 = ☐

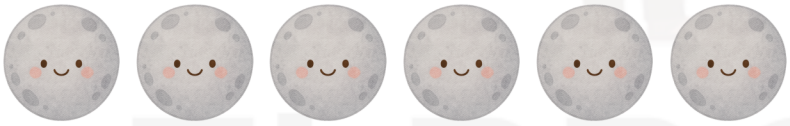

6 - 1 = ☐

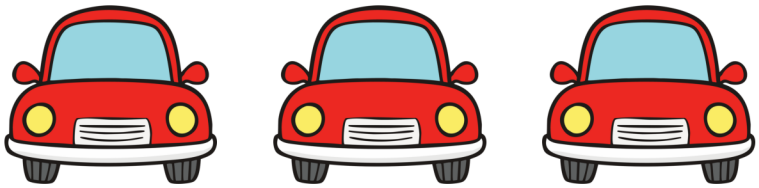

3 - 1 = ☐

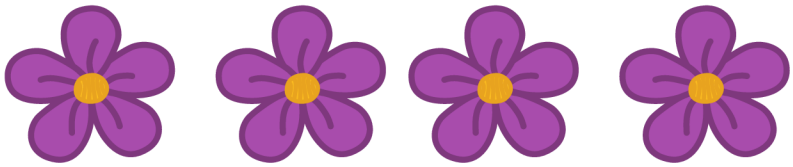

4 - 4 = ☐

Nombre: _____

El PROFE

EJERCICIOS DE RESTA

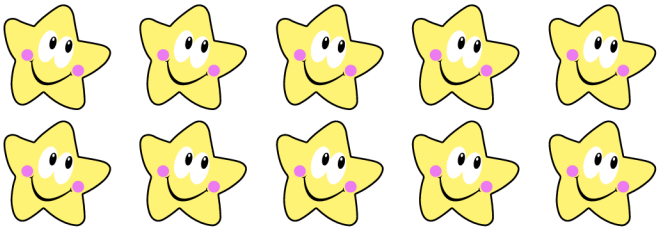

10 - 3 =

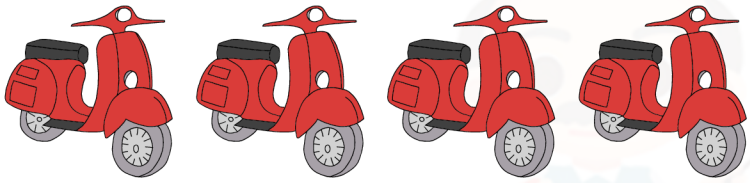

4 - 2 =

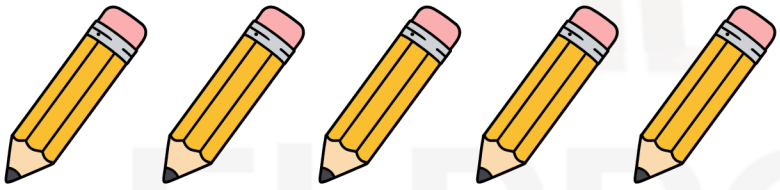

5 - 4 =

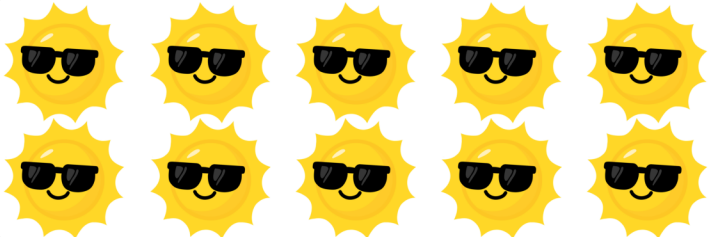

10 - 5 =

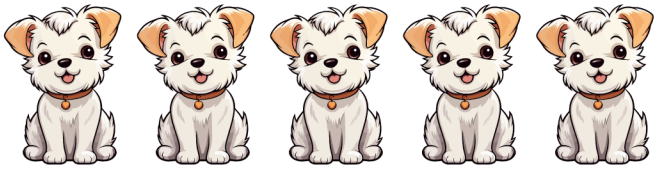

5 - 1 =

Nombre: _____

El PROFE

EJERCICIOS DE RESTA

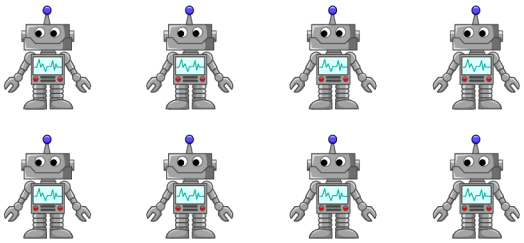

8 - 5 =

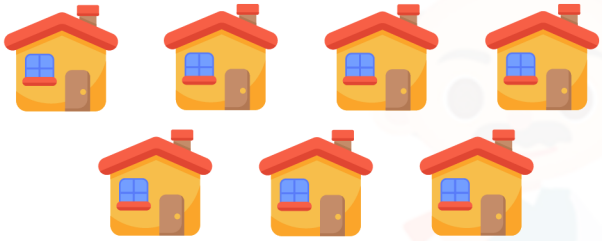

7 - 5 =

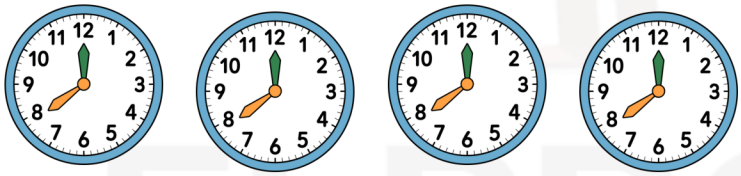

4 - 4 =

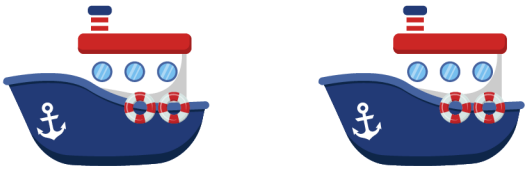

2 - 1 =

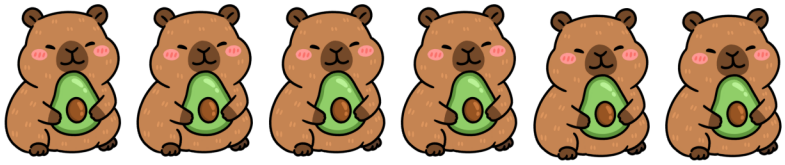

6 - 4 =

Nombre: _____

El PROFE

EJERCICIOS DE RESTA

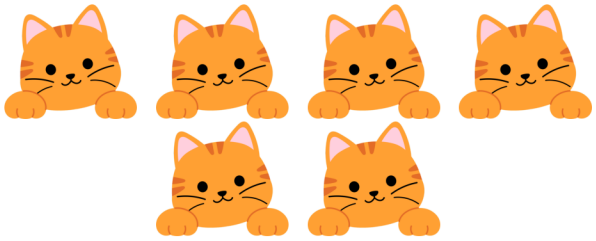

6 - 2 ☐

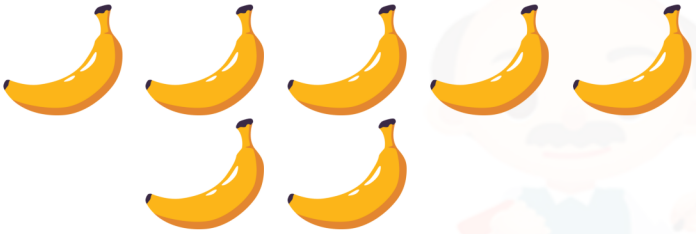

7 - 6 ☐

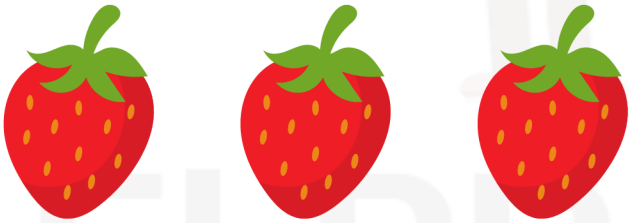

3 - 3 ☐

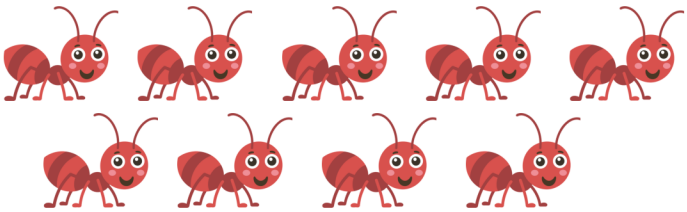

9 - 2 = ☐

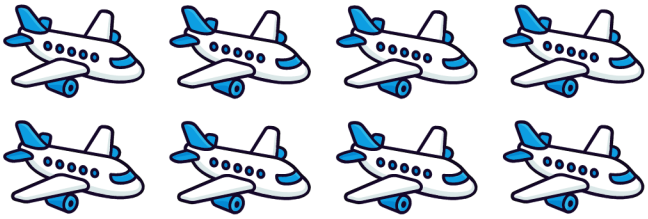

8 - 1 = ☐