Curso Técnico Superior Profissional em Tecnologias e Programação de Sistemas de Informação

Unidade Curricular: Design Hipermédia — 1 º **Ano**/1º **Semestre**

Docente: Marco Miguel Olival Olim — **Data** 02/11/2017

ESTE EXERCÍCIO PRETENDE TESTAR A INTERPRETAÇÃO DO ALUNO À APLICAÇÃO DAS PROPRIEDADES DO FLEXBOX

1. Considere o HTML com a seguinte estrutura:

```html
<!DOCTYPE html>
<html lang="en">

<head>
    <meta charset="UTF-8">
    <meta name="viewport" content="width=device-width, initial-scale=1.0">
    <meta http-equiv="X-UA-Compatible" content="ie=edge">
    <link rel="stylesheet" href="fich06.css">
    <title>FlexBox</title>
</head>

<body>
    <div class="flex-container">
        <div class="flex-item verde"></div>
        <div class="flex-item amarelo"></div>
        <div class="flex-item vermelho"></div>
    </div>
</body>

</html>
```

2. E o CSS correspondente, com os seguintes valores iniciais:

```css
.flex-container{
    display: flex;
}
.flex-item{
    width: 50px;
    height: 50px;
    border-radius: 25%
}
.verde{
        background-color: green;
}
```

Cofinanciado por:

MADEIRA 14-20 — REGIÃO AUTÓNOMA DA MADEIRA — PORTUGAL 2020 — UNIÃO EUROPEIA Fundo Social Europeu

3. Obtenha os seguintes resultados com as diferentes propriedades do flexbox:

3.1.

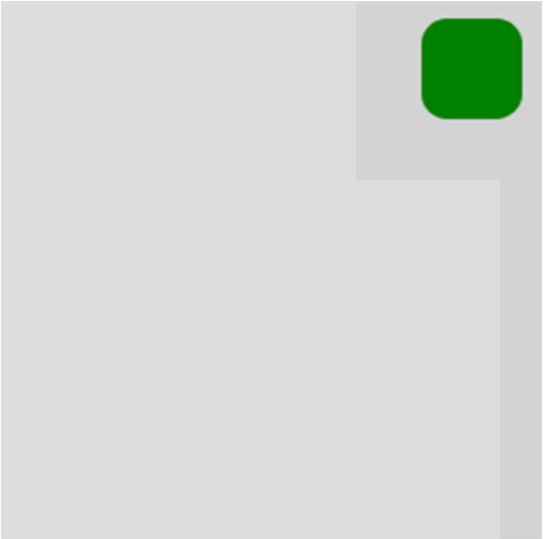

3.2.

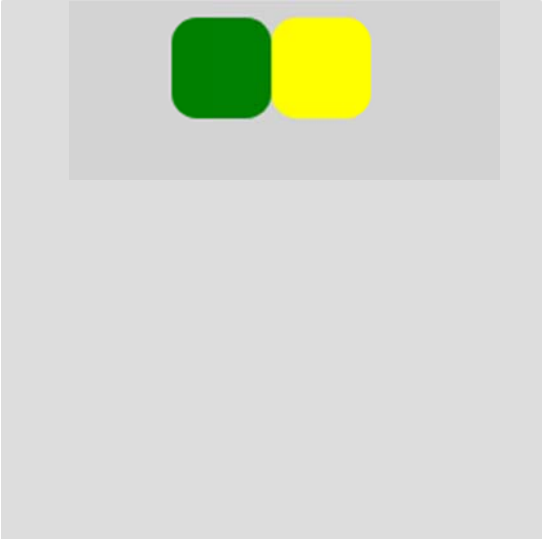

3.3.

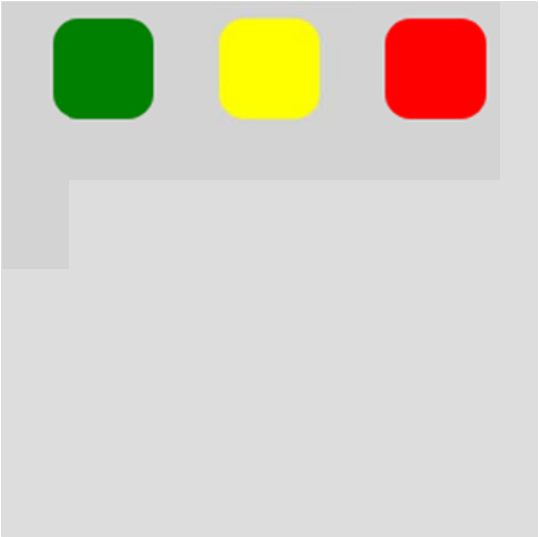

Cofinanciado por:

MADEIRA 14-20 · REGIÃO AUTÓNOMA DA MADEIRA · PORTUGAL 2020 · UNIÃO EUROPEIA Fundo Social Europeu

3.4.

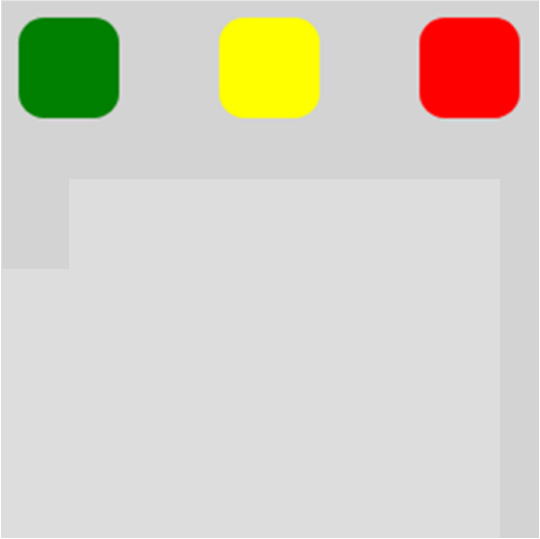

3.5.

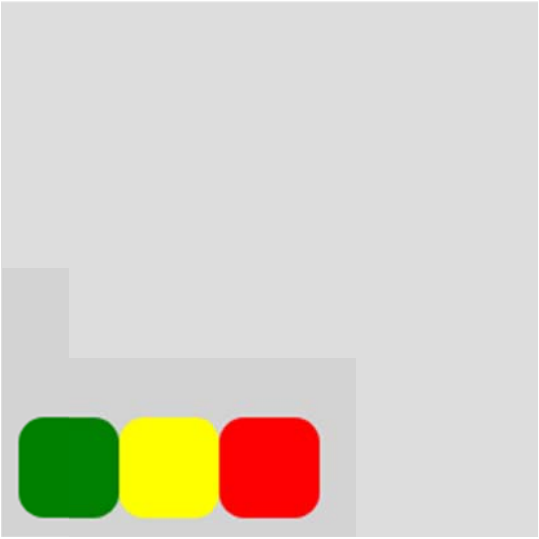

3.6.

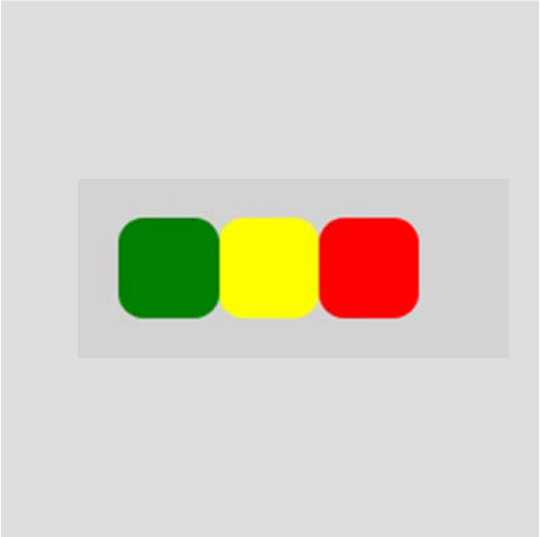

Cofinanciado por:

MADEIRA 14-20 · REGIÃO AUTÓNOMA DA MADEIRA · PORTUGAL 2020 · UNIÃO EUROPEIA Fundo Social Europeu

3.7.

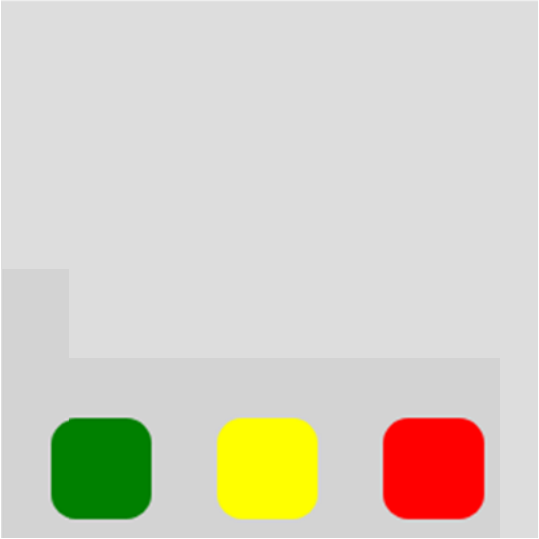

3.8.

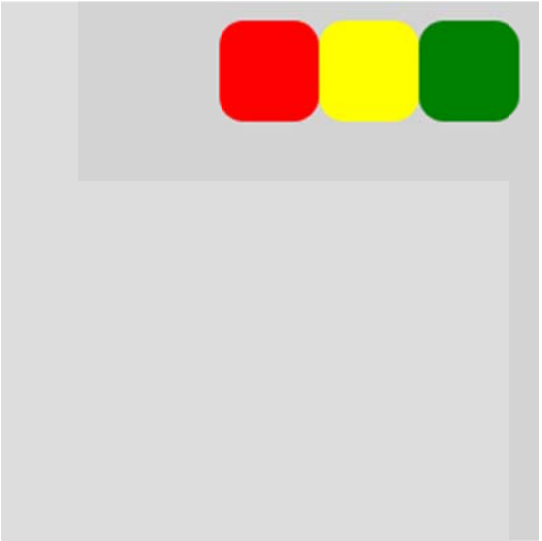

3.9.

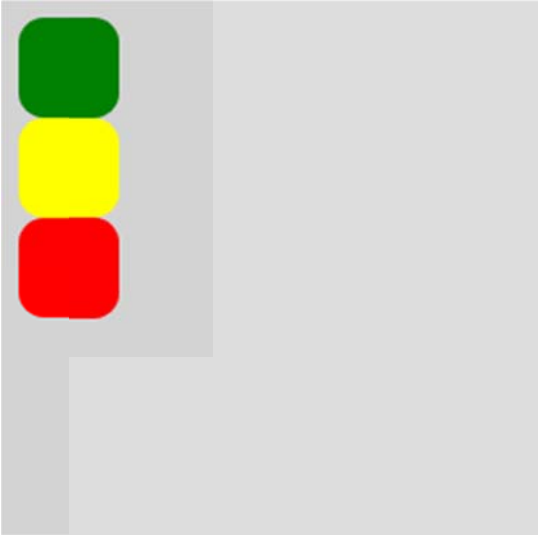

Cofinanciado por:

MADEIRA 14-20 · REGIÃO AUTÓNOMA DA MADEIRA · PORTUGAL 2020 · UNIÃO EUROPEIA Fundo Social Europeu

3.10.

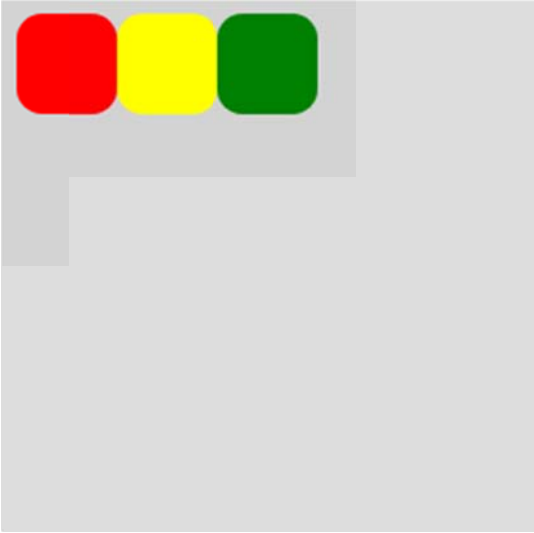

3.11.

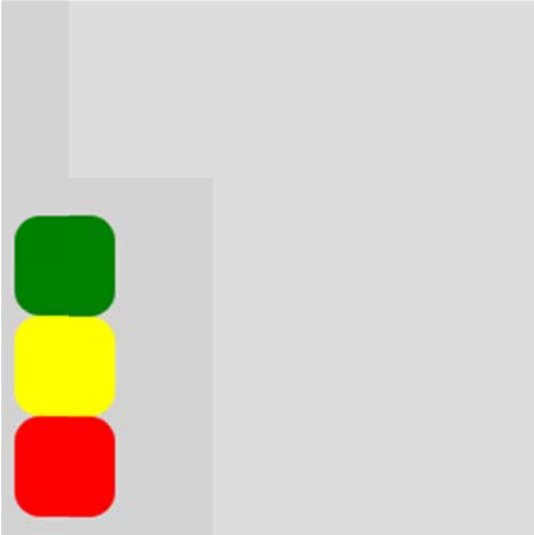

3.12.

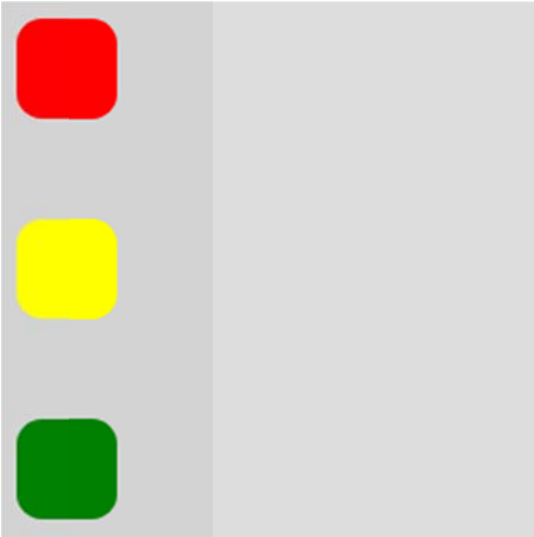

Cofinanciado por:

MADEIRA 14-20 · REGIÃO AUTÓNOMA DA MADEIRA · PORTUGAL 2020 · UNIÃO EUROPEIA Fundo Social Europeu

3.13.

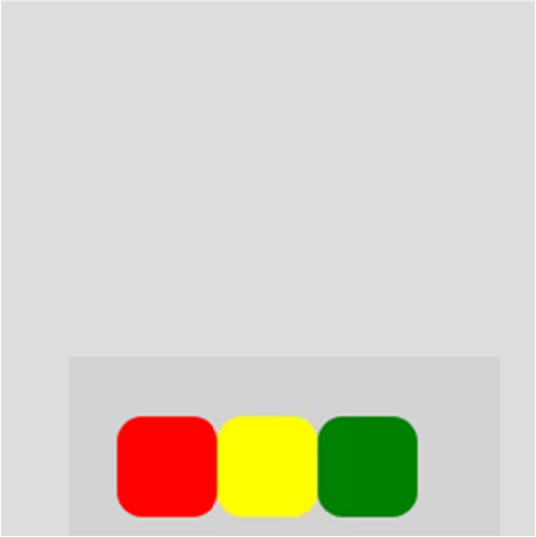

3.14.

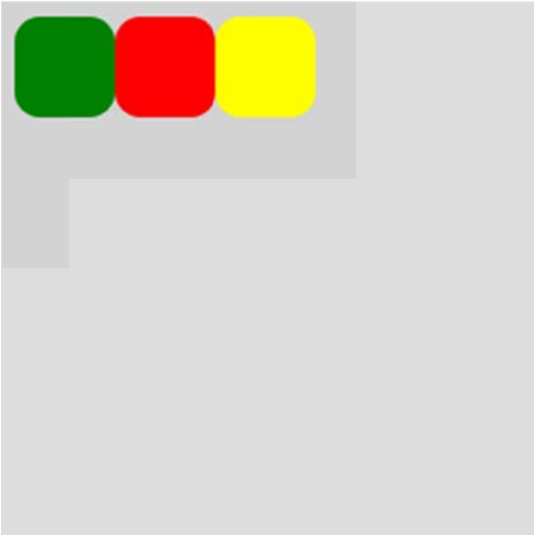

Cofinanciado por:

MADEIRA 14-20 · REGIÃO AUTÓNOMA DA MADEIRA · PORTUGAL 2020 · UNIÃO EUROPEIA Fundo Social Europeu

4. Tenha agora atenção à posição inicial dos elementos e procure obter o resultado final apresentado

4.1.

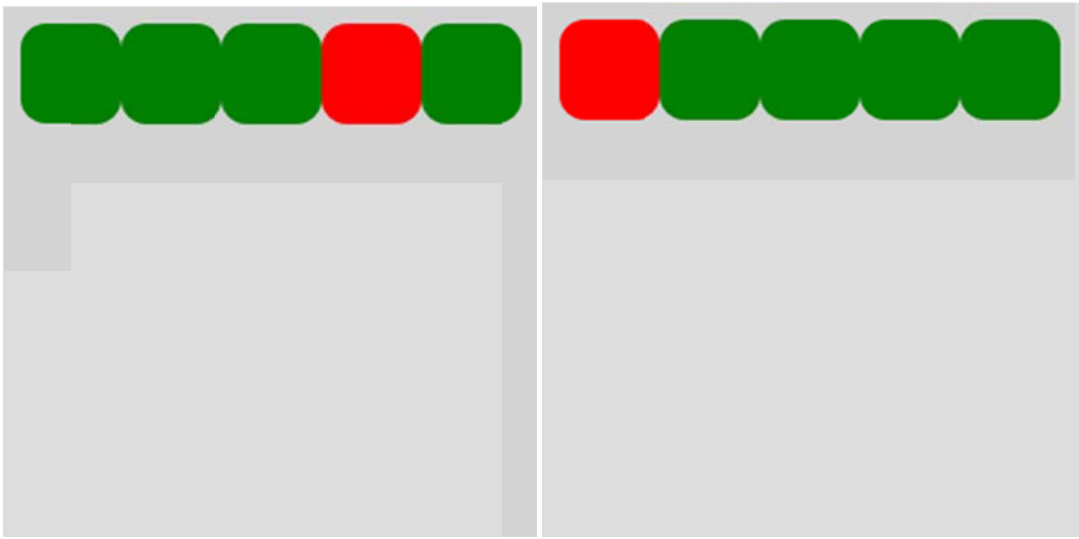

4.2.

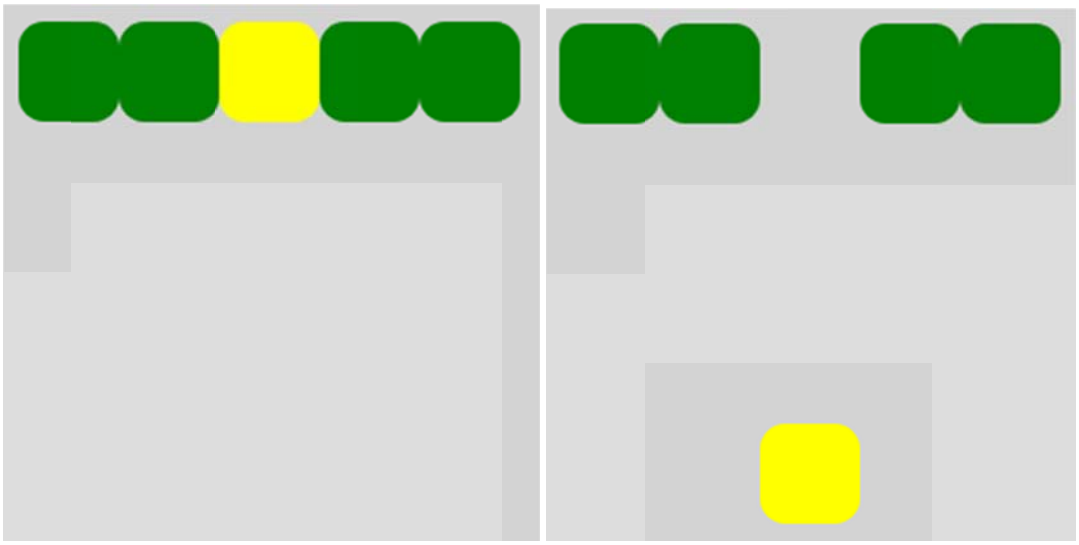

4.3.

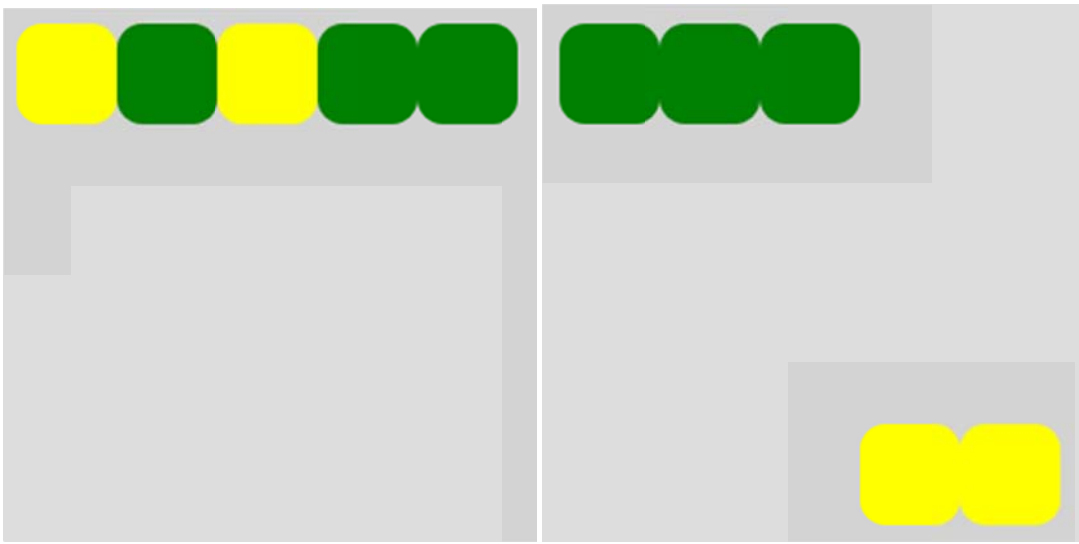

Cofinanciado por:

MADEIRA 14-20 · REGIÃO AUTÓNOMA DA MADEIRA · PORTUGAL 2020 · UNIÃO EUROPEIA Fundo Social Europeu

4.4.

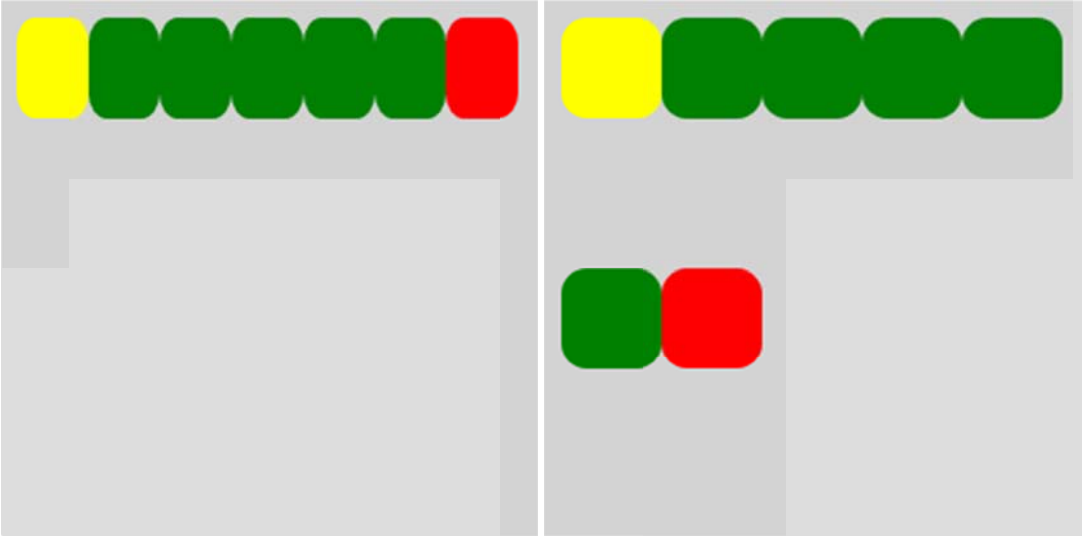

4.5.

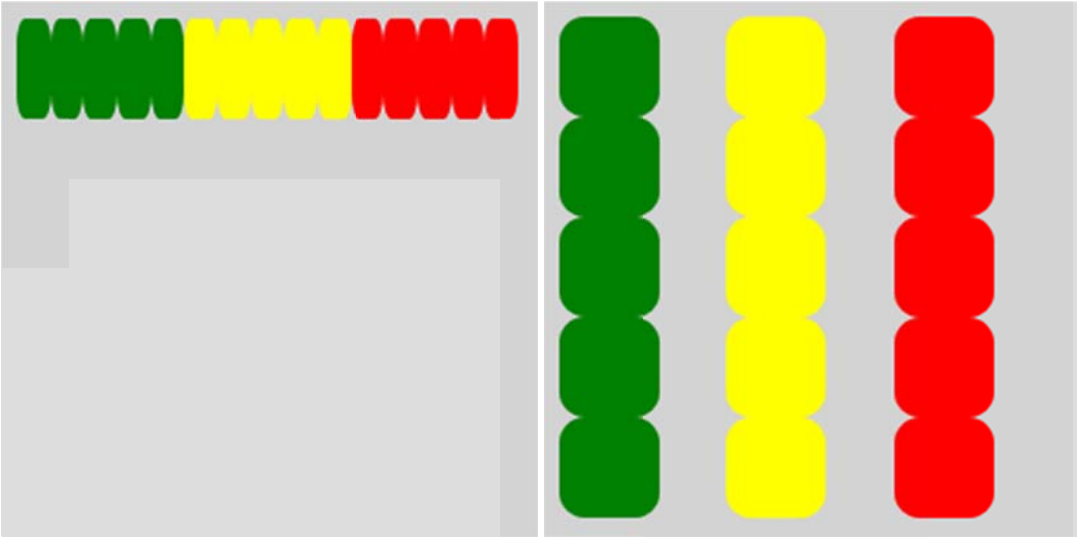

4.6.

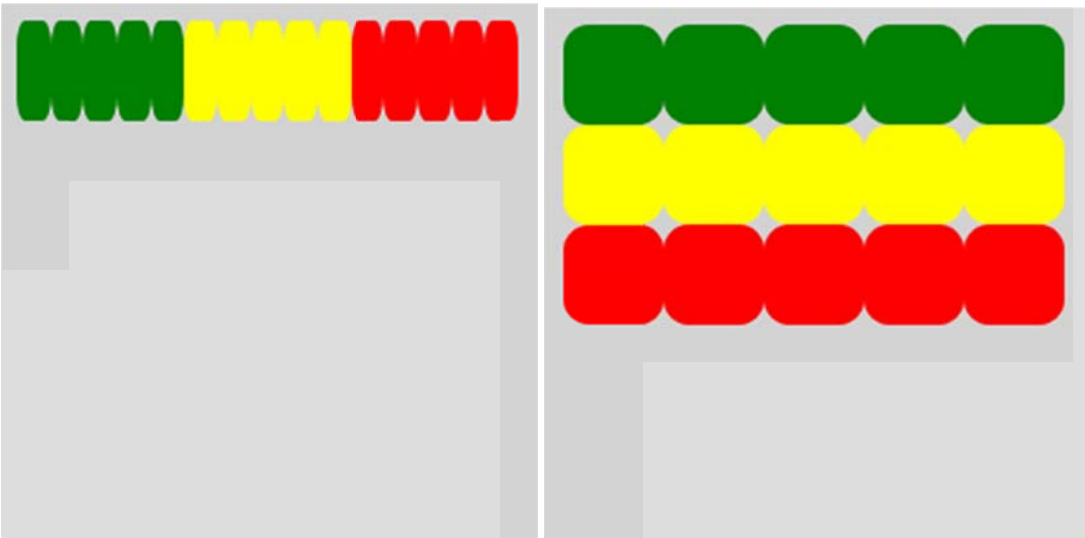

Cofinanciado por:

MADEIRA 14-20 · REGIÃO AUTÓNOMA DA MADEIRA · PORTUGAL 2020 · UNIÃO EUROPEIA Fundo Social Europeu

4.7.

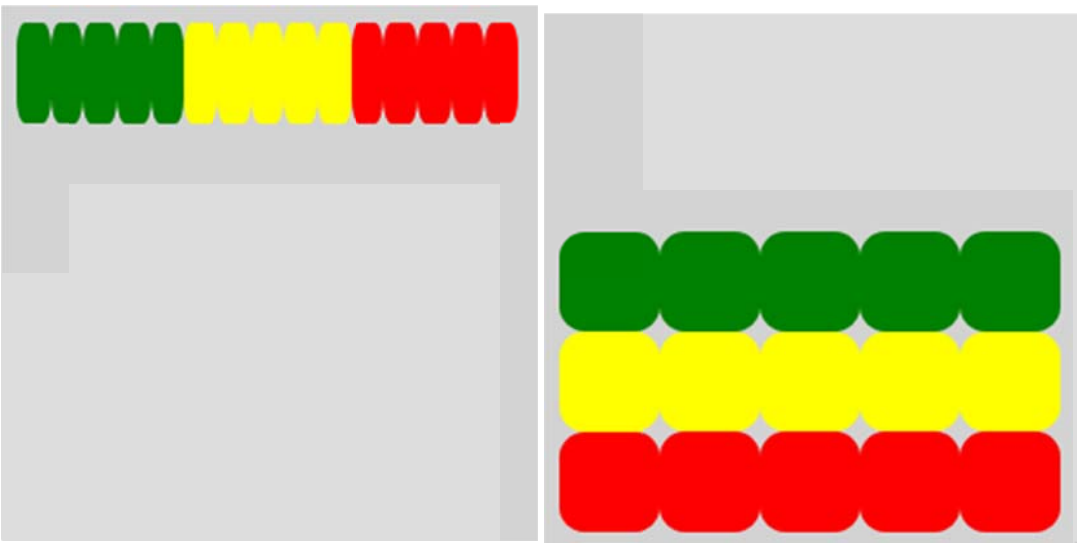

4.8.

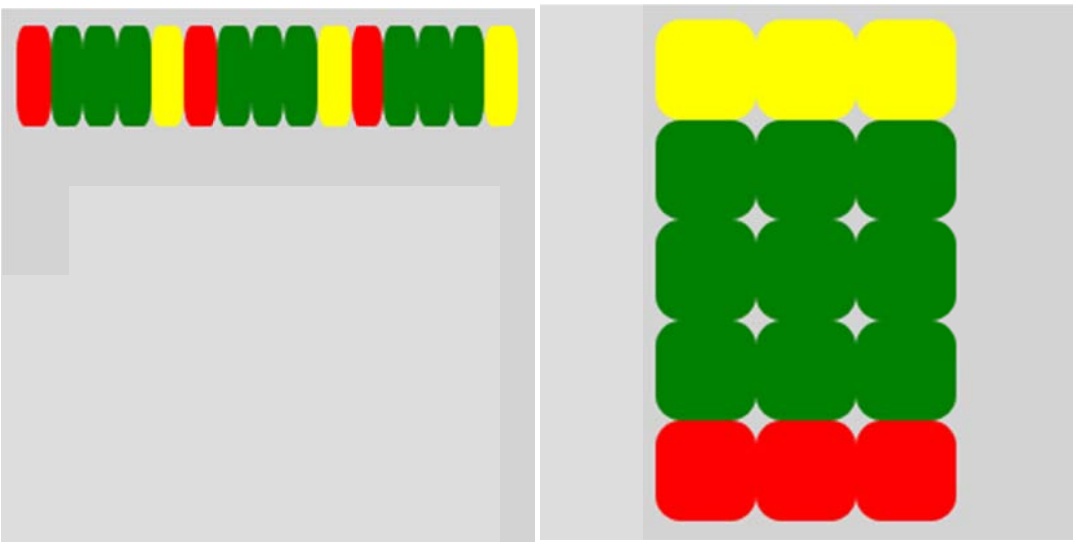

4.9.

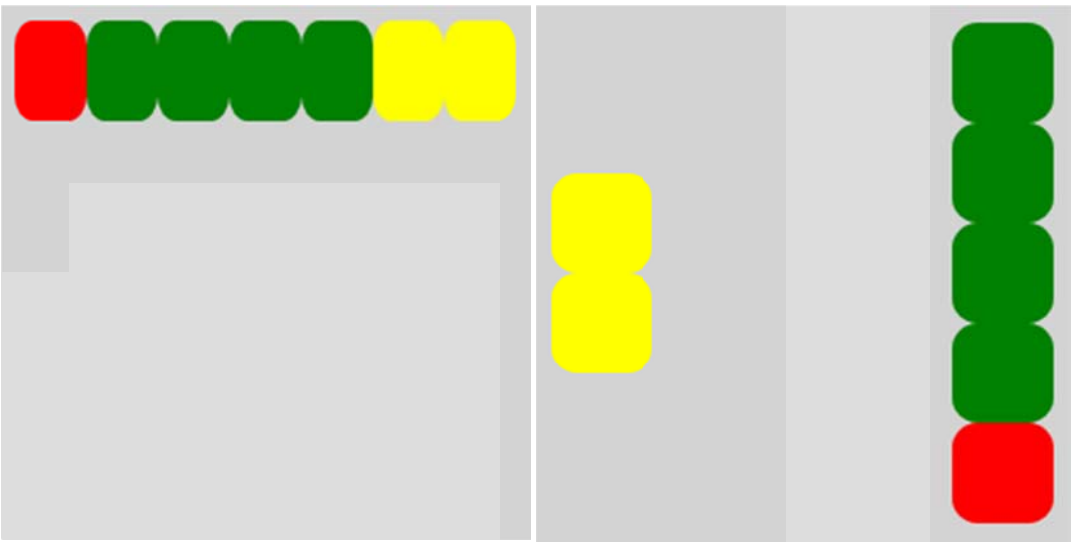

Cofinanciado por:

MADEIRA 14-20 · REGIÃO AUTÓNOMA DA MADEIRA · PORTUGAL 2020 · UNIÃO EUROPEIA Fundo Social Europeu