Name_____

All Transformations

Date_____ Period____

Graph the image of the figure using the transformation given.

1)

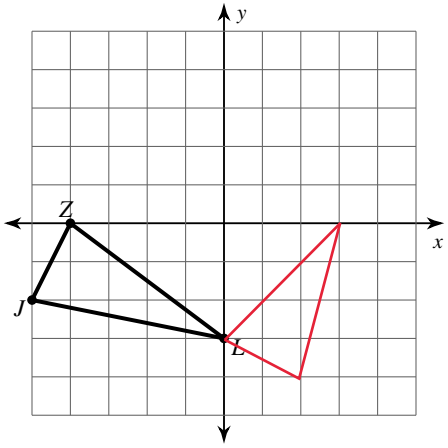

rotation 90° counterclockwise about the origin

2)

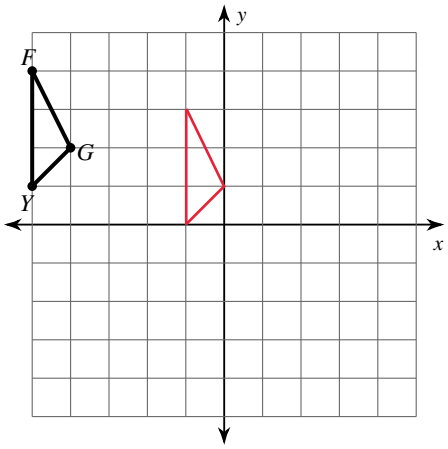

translation: 4 units right and 1 unit down

3)

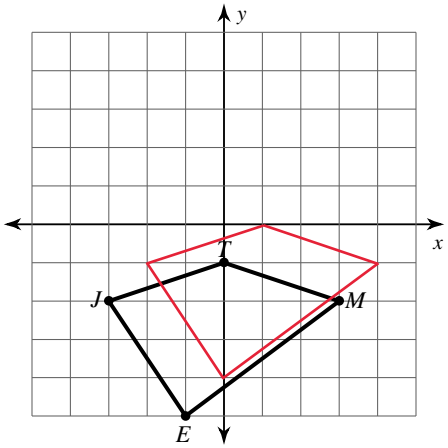

translation: 1 unit right and 1 unit up

4)

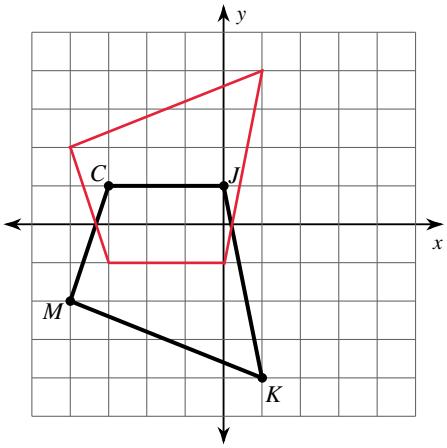

reflection across the x-axis

Write a rule to describe each transformation.

5)

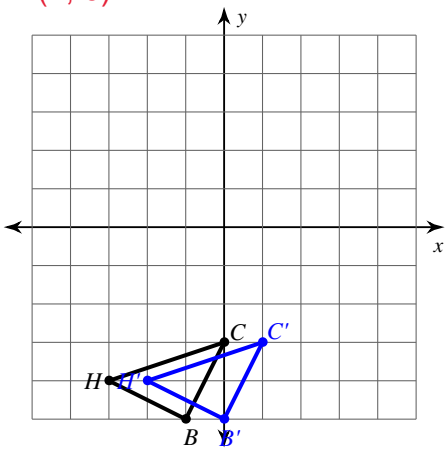

(1, 0)

6)

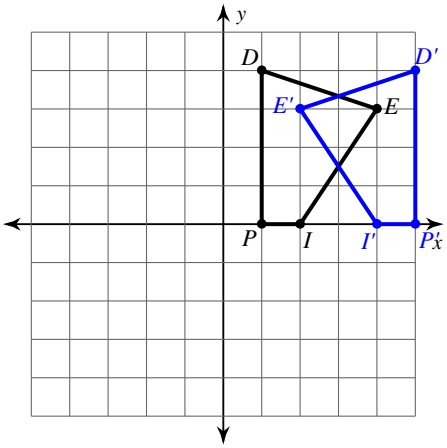

A reflection on x=3

7)

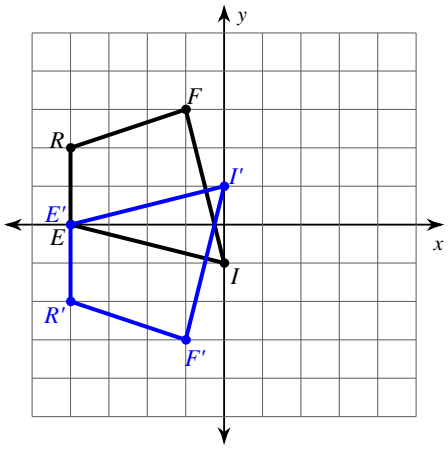

A reflection on the x axis

8)

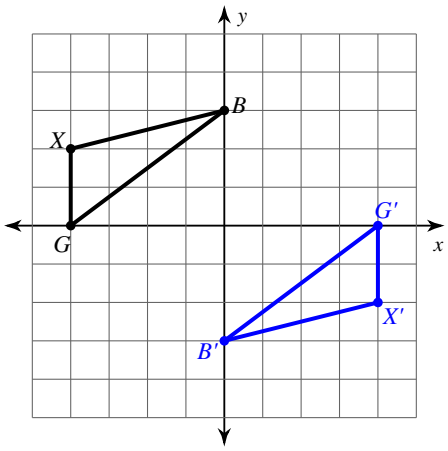

Graph the image of the figure using the transformation given.

A rotation 180 degrees clockwise about the origin

9)

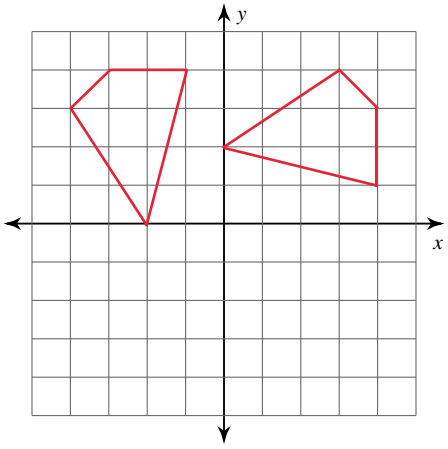

rotation 90° clockwise about the origin
$B(-2, 0)$, $C(-4, 3)$, $Z(-3, 4)$, $X(-1, 4)$

10)

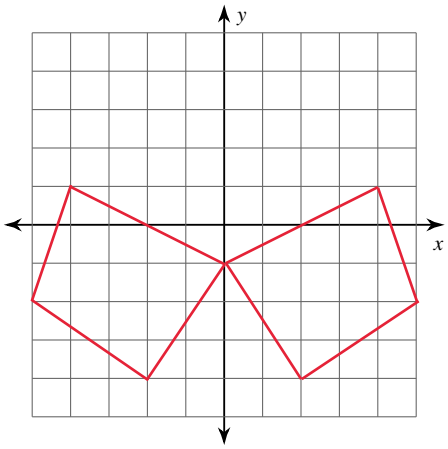

reflection across $y = x$
$K(-5, -2)$, $A(-4, 1)$, $I(0, -1)$, $J(-2, -4)$

Find the coordinates of the vertices of each figure after the given transformation.

11) rotation 180° about the origin
$E(2, -2)$, $J(1, 2)$, $R(3, 3)$, $S(5, 2)$

12) reflection across $y = 2$
$J(1, 3)$, $U(0, 5)$, $R(1, 5)$, $C(3, 2)$

13) translation: 7 units right and 1 unit down
$J(-3, 1)$, $F(-2, 3)$, $N(-2, 0)$

14) translation: 6 units right and 3 units down
$S(-3, 3)$, $C(-1, 4)$, $W(-2, -1)$

Name_____

All Transformations

Date_____ Period____

Graph the image of the figure using the transformation given.

1)

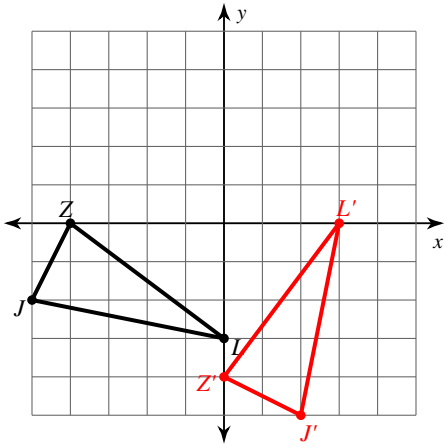

rotation 90° counterclockwise about the origin

2)

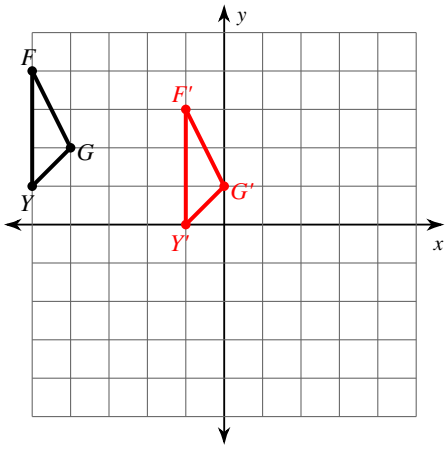

translation: 4 units right and 1 unit down

3)

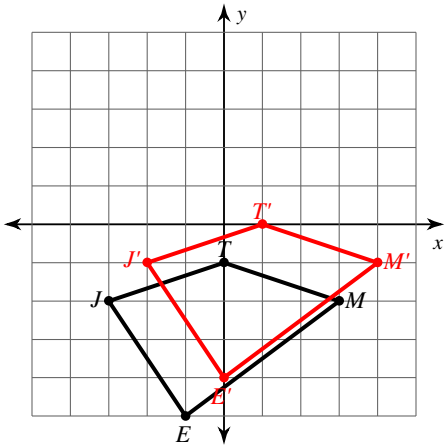

translation: 1 unit right and 1 unit up

4)

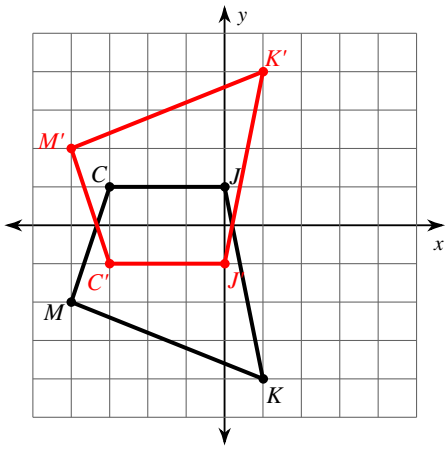

reflection across the x-axis

Write a rule to describe each transformation.

5)

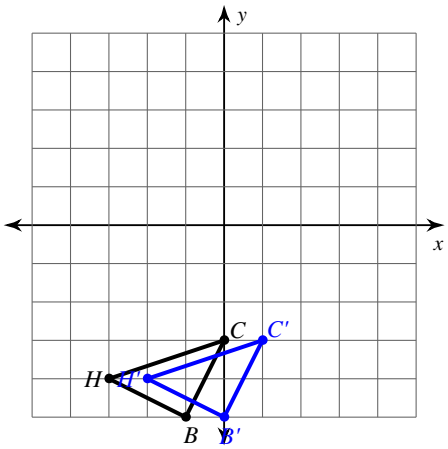

translation: 1 unit right

6)

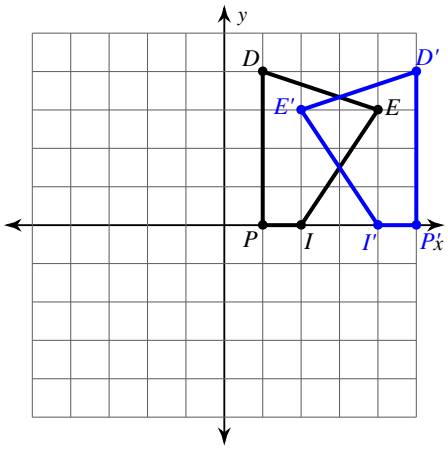

reflection across $x = 3$

7)

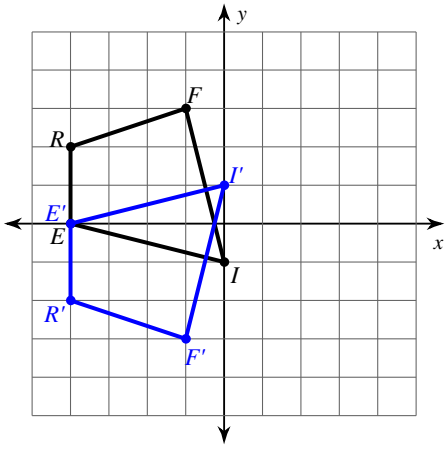

reflection across the x-axis

8)

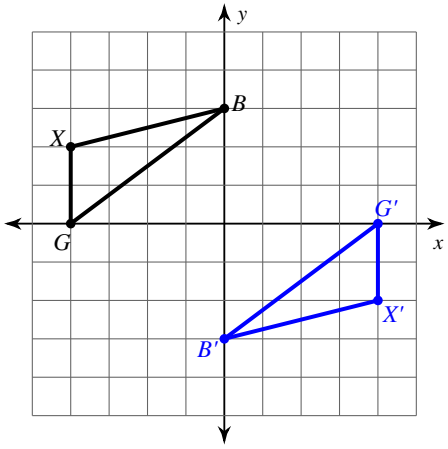

rotation 180° about the origin

Graph the image of the figure using the transformation given.

9)

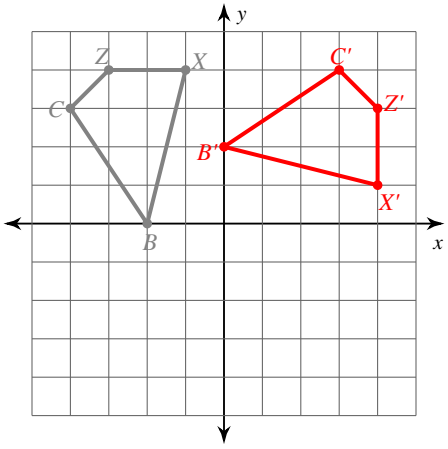

rotation 90° clockwise about the origin
$B(-2, 0)$, $C(-4, 3)$, $Z(-3, 4)$, $X(-1, 4)$

10)

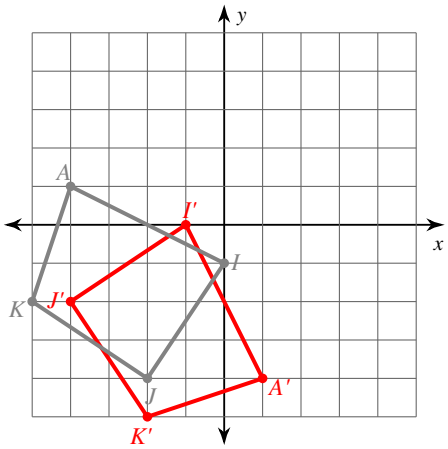

reflection across $y = x$
$K(-5, -2)$, $A(-4, 1)$, $I(0, -1)$, $J(-2, -4)$

Find the coordinates of the vertices of each figure after the given transformation.

11) rotation 180° about the origin
$E(2, -2)$, $J(1, 2)$, $R(3, 3)$, $S(5, 2)$

$E'(-2, 2)$, $J'(-1, -2)$, $R'(-3, -3)$, $S'(-5, -2)$

12) reflection across $y = 2$
$J(1, 3)$, $U(0, 5)$, $R(1, 5)$, $C(3, 2)$

$U'(0, -1)$, $R'(1, -1)$, $C'(3, 2)$, $J'(1, 1)$

13) translation: 7 units right and 1 unit down
$J(-3, 1)$, $F(-2, 3)$, $N(-2, 0)$

$J'(4, 0)$, $F'(5, 2)$, $N'(5, -1)$

14) translation: 6 units right and 3 units down
$S(-3, 3)$, $C(-1, 4)$, $W(-2, -1)$

$S'(3, 0)$, $C'(5, 1)$, $W'(4, -4)$

Create your own worksheets like this one with **Infinite Geometry**. Free trial available at KutaSoftware.com