Kabojja Junior School
P.5. Term I Holiday Work Set I 2020
English

Name:_____Stream:_____

SECTION A

Sub-section I

Use the correct form of the words in brackets to complete the sentences.

1. Susan is _____ to her parents. (lie)
2. He bought the _____ coat in the shop. (expensive)
3. All the _____ who applied for the job failed the interview. (apply)
4. Some of the pupils _____ punished for failing the test. (to be)
5. The soldiers were told to destroy the _____ weapon. (danger)
6. The women _____ watched the attack on their village. (help)
7. We shall do all the work _____. (self)

For numbers 8 –12, fill the gaps in the sentences with the most suitable word or group of words.

8. She has been waiting for the train _____ morning.
9. The hunter _____ shot the lion has been praised.
10. My father promised to think _____ my request.
11. She has gone to the nearest _____to buy a litre of milk.
12. He failed the exam _____ he put in a lot of effort.

For numbers 13 –14, arrange the given words in alphabetical order.

13. stay, slow, smart, sparrow

    _____

14. drum, dread, draw, drip

    _____

Rewrite the sentences giving a single word for the underlined group of words.

15. My father and mother are fond of watching television.

_____

16. The dog made loud sounds when it saw the thieves.

_____

17. The doctor told the people who had gone for treatment to move out of the wards.

_____

For questions 18 – 20, write the given abbreviations in full.

18 P.T.O. _____

19. sh. _____

20. won't _____

Rewrite the following sentences giving the plural form of the underlined noun.

21. The chimney shone white in the afternoon sun.

_____

22. Some of the luggage dropped from the bus as it tried to negotiate a sharp corner.

_____

23. The concert was attended by the head-of-state.

_____

24. This antiseptic kills the bacterium in the wound.

_____

For numbers 25 - 28, give the opposite of the underlined words.

25. The music in the theatre is playing softly.

_____

26. Her nephew is a doctor in Mengo Hospital.

_____

27. The pupils found their books in the thick forest.

_____

28. He is not a cruel man.

_____

For numbers 29 – 30, use the given words to write sentences to show that you know the difference in their meaning.

29. break

_____

30. brake

_____

Sub-section II

For numbers 31 – 50, rewrite the sentences as instructed in brackets.

31. Kapere is stronger than Nkejje.
(Rewrite the sentence beginning: Nkejje .....)

_____

_____

32. None of the pupils in our class failed the English test.
(Rewrite the sentence beginning: All.....)

_____

_____

33. My mother doesn't eat pork. My mother doesn't eat mutton.
(Rewrite as one sentence using: .....neither.....nor.....)

_____

_____

34. Tom writes well. He can win the competition.
(Join into one sentence using: .....enough.....)

_____

_____

35. Jane will get a prize. She has to get a first grade in the end of term exams.
(Join into one sentence beginning: If.....)

_____

_____

36. Jojjo washed the plates. He went to town to buy a new shirt.
(Join into one sentence beginning: Having .....)

_____

37. The Pygmies are very short people.

(Rewrite the sentence beginning: What…….)

_____

_____

38. A lion is a fierce animal. A tiger is a fierce animal.

(Rewrite as one sentence using: ……as……as…….)

_____

_____

39. He has not been coming to school since last week.

(Rewrite the sentence using: ……for……)

_____

_____

40. The builders have to work hard. They will not complete the house on time.

(Join into one sentence using: ……unless……)

_____

_____

41. Doctors treat patients every day.

(Rewrite the sentence beginning: Patients……..)

_____

_____

42. The pupils were given enough food. They did not get satisfied.

(Rewrite the sentence beginning: Although ……..)

_____

_____

43. Tom said, "I will visit my aunt tomorrow."

(Rewrite the sentence beginning: Tom said that …….)

_____

_____

44. Kopo is going to the police station. Amolio is going to the police station.

(Rewrite as one sentence beginning: Both…….)

_____

_____

45. Sarah was told to throw away all the books that had no use.

(Rewrite the sentence ending: ……..……books.)

_____

_____

46. The question was very difficult. The P. 3 pupils could not answer it.

(Rewrite one sentence using: ……too……to……..)

_____

_____

47. He is not a player in the school football team,……?

(Rewrite and complete the statement with a suitable question tag.)

_____

_____

48. He is very young. He cannot start school now.

(Join into one sentence using: …….. enough……)

_____

_____

49. Elephants live in the bush. Antelopes live in the bush.

(Rewrite as one sentence using: ……and so……)

_____

_____

50. He is the boy. His brother won "The New Vision" award.

(Rewrite as one sentence using: …….whose ……)

_____

_____

SECTION B:

51. **<u>Read the poem given below and answer the questions that follow in full sentences.</u>**

THE HONEST MECHANIC

Toolbox in the hand very early every morning,
The honest mechanic goes to the garage
To repair burst car tyres with spanner and tubes
So that you can drive safely and comfortably.

Toolbox in the hand very early every morning,
The honest mechanic goes to his place of work
To repair broken down engines and gearboxes
So that you can drive safely and smoothly.

Seated in a strong and reliable breakdown
The honest mechanic is called in the afternoon
To tow broken down cars to the garage
So that they are soundly repaired for safe use.

Toolbox in the hand very late every evening,
The hungry, tired mechanic goes home every evening
To take food, clothes and other comforts to his family
So that they can stay happy, hopeful and united.
(**Faith Mbire, P5 K**)

Questions

1. What is the poem about?

_____

2. How many stanzas does the poem have?

_____

3. Who wrote the above poem?

_____

4. According to the poem, why do you think the mechanic is always tired in the evening?

_____

5. Which line in the third stanza talks about safe and smooth driving?

_____

6. Why does the mechanic carry the toolbox to the garage?

_____

7. What does the mechanic use to repair tyres?

_____

8. How does the mechanic transport broken down cars to the garage?

_____

9. Give one word or group of words that can be used to mean the same as "soundly" in the poem.

_____

10. What does the mechanic repair in the second stanza?

_____

52. **Read the passage below and ,in full sentences, answer the questions that follow.**

BALU LOSES ELECTIONS FOR GAMES PREFECT AT FFENE PRIMARY SCHOOL

Ffene Primary School organises elections for prefects in the second week of September every year. The prefects are elected to help teachers in maintaining discipline and order in the school. The exercise always starts with picking forms from Mr. Pingu, the chairperson of the body that organises elections in the school. After filling the forms, the pupils wishing to stand in the elections then look for three teachers on the staff to support them by signing on the forms. The signed forms are then returned to the committee made up of seven teachers and two pupils from P. 7. The committee then writes a list of pupils allowed to contest for different posts.

Last year Balu decided to take part in the elections for prefects. He picked, filled and had his forms signed by Mr. Oto, his science teacher, Miss. Abo, his teacher of English and Mrs. Kuno, his teacher of Mathematics. He returned the forms to the organizing committee. He was lucky because the committee allowed him to contest for the post of Games Prefect.

At first Balu's campaigns went well in P. 3, P. 4 and P.5. Things started going wrong in P. 6 when the pupils in the class asked him to tell them the game he participated in. Balu had no answer as he had none. To make matters worse, he tried to bribe the pupils with sweets. On 11th September, which was the election day, Balu came second after losing to Ekemu, who was the captain of the school football team. Kato, the other pupil who contested for the same post came third in the election.

Questions.

1. According to the passage, which school organised the elections for prefects?

_____

_____

2. When were the elections for prefects held last year?

_____

3. How many members make up the committee for the electing prefects in the school?

_____

4. Who was the chairperson of the committee at the time the elections were held?

_____

5. How are prefects in the school helpful to the teachers?

_____

6. What should a person intending to become a prefect do before he/ she is given permission to contest?

_____

7. Why do you think the committee asks pupils intending to become prefects to be supported by their teachers?

_____

8. How many pupils contested for the post of Games Prefect?

_____

9. Why do you think Balu bought sweets for the pupils?

_____

10. Who was Balu's Science teacher?

_____

53. **The notice below was written by Mr. Sonde, the head of Music, Dance and Drama in Kapata Primary School, on the 12th February, 2015. Read it carefully and answer the questions that follow in full sentences.**

DRAMA ! DRAMA! DRAMA!

The pupils and parents of Kapata Primary School are invited to watch a play entitled "LEAD A CLEAN LIFE". The play will be performed by Angazi Actors, the P. 4 drama group.

When:	Saturday, 8th March, 2015.	
Time:	2.30 p.m. – 3.00 p.m.	
Where:	In the school Dining Hall	
Fee:	Pupils:	Free
	Parents:	sh.5000 each
	Disabled:	Free

COME ONE COME ALL!
Sonde (Mr)
(HEAD MDD)

Questions.

1. Who wrote the notice?

_____

_____

2. When was the notice written?

_____

_____

3. What was the notice about?

_____

_____

4. For whom was the notice written?

_____

_____

5. In which school was the play staged?

_____

_____

6. When was the play staged?

_____

_____

7. Who staged the play?

_____

8. Peter was one of the performers. In which class was Peter?

_____

_____

9. Why do you think the disabled were not charged to watch the play?

_____

_____

10. Where was the play staged?

_____

_____

54. **<u>The sentences below are in wrong order. Rearrange them correctly so that they form a meaningful story.</u>**

(a) His uncle was inviting him to attend his wedding ceremony during the holiday.

(b) First, he travelled by ferry from Kalangala Island to Entebbe.

(c) Last week, Henry received a letter from his uncle who lives in Katakwi.

(d) So, when Henry got holidays, he prepared for his journey to Katakwi.

(e) He then boarded a train at Kampala Railway station.

(f) When he received the letter, he was delighted about the invitation.

(g) Together, they travelled to Katakwi in his uncle's car.

(h) He found his uncle and cousins waiting for him.

(i) The train arrived at Soroti Railway Station at 10:00 a.m. the following day.

(j) At Entebbe, he boarded a taxi to Kampala.

55. **<u>Use the words given below to fill in the blank spaces correctly</u>**.

Information, Dear, room, Headmistress, immediately, daughter, police, sincerely, prefect, matron.

Chepkube Girls' Secondary School,
P.O. box 525,
Kapenguria,
10th April, 2015

_____ Dr. Amaka Mazibu,

This is to inform you that your _____ Lunkuse Joyce went missing from School on 9th April. We got a report from the _____ in charge of the dormitory that she did not return to her _____ after night studies which end at 9:00 p.m. The class _____ says that she left the classroom at about 8:15 p.m. and did not return. We have informed the _____ and they are carrying out investigations.

If you have any _____ regarding her whereabouts, please call us and let us know. In case you don't have, we shall be glad if you come to school _____.

We shall appreciate your cooperation on this matter.

Yours _____,
Sr Mary Euphrasia
(_____)

Kabojja Junior School
P. 5 Term Holiday Work 2020 (Set I)
Mathematics

Name: _____ **Stream** _____

Section A:

1. Subtract: 79 from 103.

2.

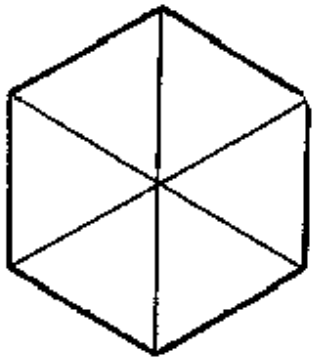

Shade $\frac{2}{3}$ of the figure below.

3. Write XLIX in Hindu Arabic numerals.

4. List down the first 3 multiples of 4.

5. Given that 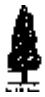 represents 10 trees, how many trees are represented by:

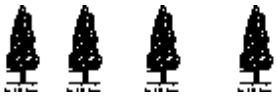 ?

6. Kato planted 11 trees in a straight line 2 metres from one tree to another. What was the distance between the first and last tree.

7.

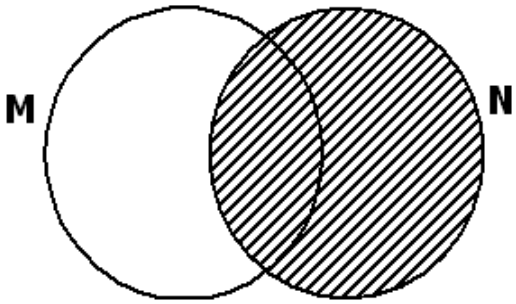

Describe the shaded part in the Venn diagram below.

8.

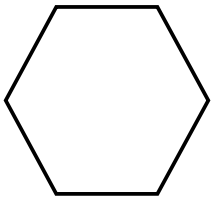

What name is given to the figure below?

9. Round off 7489 to the nearest hundred.

10. Simplify: 7y + 3x + 2y + 5x.

11. A workman started working at 8 o'clock and spent 2 hours and 30 minutes doing the work. At what time did he complete the work?

12.

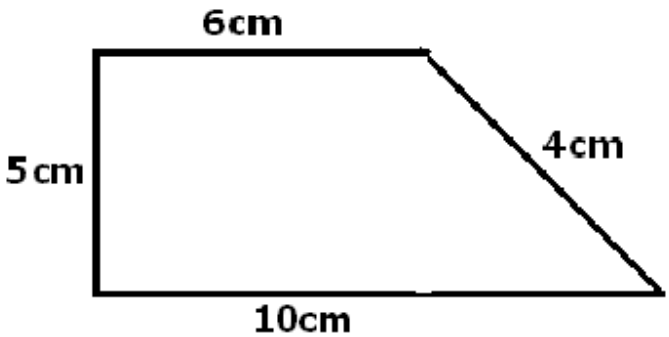

Find the perimeter of the figure below.

13. There are 158 pupils in P. 4. If there are 74 girls in the class, how many boys are in the class?

14. Subtract: $\frac{5}{7} - \frac{3}{7}$

15. Find the next number in the sequence: 7, 12, 17, 22, _____.

16. Write down the factors of 18.

17. A book costs Shs. 3,500. Find the cost of 3 similar books.

18. Find the missing number: 36 ÷ $\boxed{}$ = 9.

19.

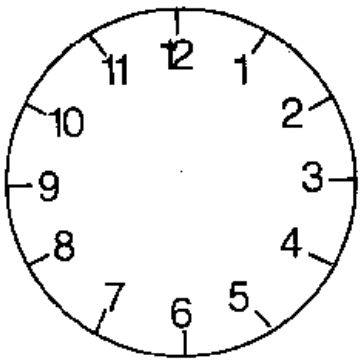

Show a half past 11 o'clock on the clock face below.

20. Add:

	Kg	g
	2	650
+	5	300

Section B

21(a) List the first four even numbers. **(2 marks)**

(b) List odd numbers between 3 and 11. **(2 marks)**

(c) Find the sum of the numbers listed in (b) above. **(2 marks)**

22. Given that set Y = {all vowel letters} and

Set T= {the first five letters of the alphabet}

(a) List all members of set Y. **(1 mark)**

(b) Write all members set T. **(1 mark)**

(c)

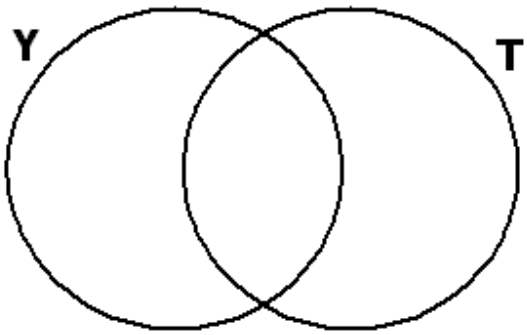

Use the information above to complete the Venn diagram below. **(3 marks)**

23(a) Add: $1\ ^{5}/_{8} + 2\ ^{2}/_{8}$ **(2 marks)**

(b) What is ¼ of 16 oranges? **(2 marks)**

(c) Francis had $^{7}/_{9}$ of sugarcane. He gave Tom $^{5}/_{9}$, what fraction did he remain with? **(2 marks)**

24. Use <, > or = to complete the mathematical statements. **(1 mark each)**

(a) A third_____ $^{1}/_{3}$

(b) XXXI _____ XLIV

(c) 5x3 _____ 24 ÷ 2

(d) 2 metres _____ 100cm

25.

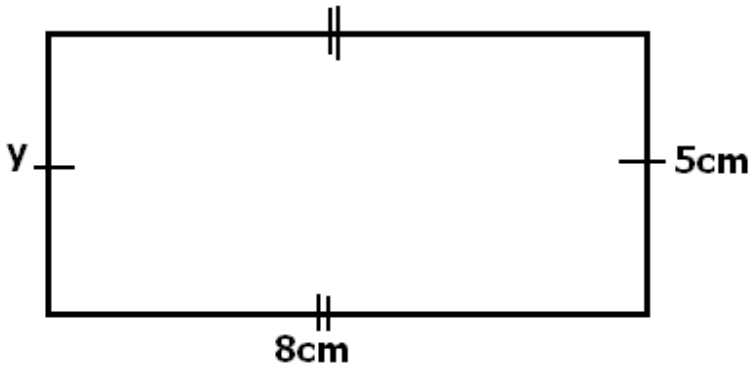

The figure below is of a rectangle.

(a) What is the value of y? **(1 mark)**

(b) Work out the area of the figure. **(2 marks)**

(c) What is the perimeter of the figure? **(2 marks)**

26. Find the missing number in the boxes.

(a) $\square + 7 = 19$ **(2 marks)**

(b) $15 - \square = 7$ **(2 marks)**

27. Janet is 18 years old. Peter is 5 years younger than Janet.

(a) How old is Peter? **(2 marks)**

(b) Find their total age. **(2 marks)**

(c) How old will Janet be after 3 years from now? **(2 marks)**

28. Below is a price list of some items in Mr. Kisaka's shop.

1 Kg of sugar costs shs.2500

1 bar od soap costs shs. 4000

1 packet of salt costs shs. 600

(a) Madina bought 2 Kg. of sugar. How much did she pay? **(2 marks)**

(b) Adrian bought 1 bar of soap and 2 packets of salt. How much did he pay? **(2 marks)**

(c) How much money did Madina and Adrian spend altogether? **(2 marks)**

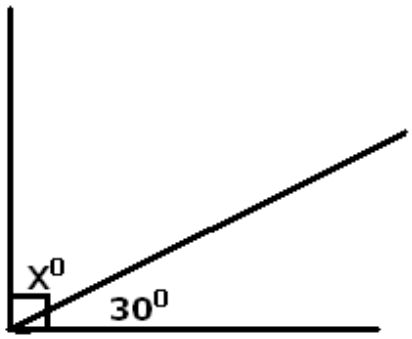

29(a) Find the size of angle x in the figure below. **(2 marks)**

(b) Draw a cuboid in the space provided below. **(2 marks)**

30(a) Find the difference of the value of 3 and 5 in 2,305. **(2 marks)**

(b) Expand 25,836 using values. **(2 marks)**

31(a) Subtract: **(2 marks)**

```
   5 6 4 1
-    3 5 9
_________
_________
```

(b) Change 123_{five} to base ten. **(2 marks)**

32.

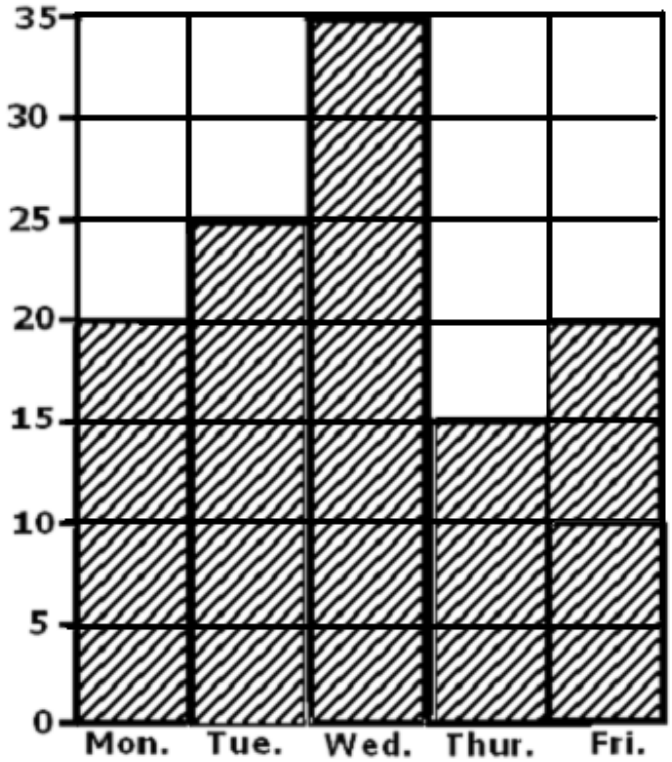

The graph shows the number of books used in a P. 5 stream School in a certain week. Use the graph below and answer the questions that follow:

(a) Which day has the largest number of books used? **(1 mark)**

(b) On which days was the same number of books used?

(c) What is the lowest number of books used?

(d) Find the total number of books used in a week?

Kabojja Junior School
P. 5 Term I Holiday Work 2020 (Set I)
Religious Education
Time allowed: 1 hour and 15 minutes

Name: _____ Stream: _____

On each number in this paper, answer either Christianity or Islamic questions but not both.

SECTION A:

1. **Either**: What is faith?

_____

Or: What is Islam?

_____

2. **Either**: Who is the father of all believers according to the Christian faith?

_____

Or: Who is said to be the father of all believers in Islam?

_____

3. **Either**: Name one son of Isaac.

_____

Or: Name one of prophet Muhammad's sons.

_____

4. **Either**: Mention one way Abraham showed his faith to God.

_____

Or: Mention one way prophet Ibrahim showed his faith to Allah.

_____

5. **Either**: What was the first miracle to be performed by Jesus?

_____

Or: Who was the first prophet in Islam?

_____

6. **Either**: Give one reason why God chose Moses to lead the Israelites out of Egypt.

_____

Or: Give one reason why the Israelites feared the pharaoh of Egypt before Moses took them to the Promised Land.

_____

7. **Either:** Name the place where Moses received the Ten Commandments.

_____

Or: Name the country Where prophet Musa was born.

_____

8. **Either**: Why did God create man?

_____

Or: Why did Allah create man?

_____

9. **Either**: How does one become a Christian?

_____

Or: How does one become a Muslim?

_____

10. **Either**: In which book of the Bible do we find the story of creation?

_____

Or: What is the first chapter in the Qu'ran?

_____

11. **Either**: What did God create on the second day?

_____

Or: Mention one item from which the idols were made during prophet Ibrahim's time.

_____

12. **Either**: What should a Christian do after sinning?

_____

Or: What should a Muslim do after disobeying Allah?

_____

13. **Either**: What is meant by the term Lent in Christianity?

_____

Or: What is meant by the term 'Adhan' in Islam?

_____

14. **Either**: Name the person who led the Israelites to the Promised Land.

_____

Or: Name the prophet Allah sent to the people before He sent the floods.

_____

15. **Either**: What lesson do Christians learn from the story of the Good Samaritan?

_____

Or: What lesson do Muslims learn from the life style of prophet Muhammad?

_____

16. **Either**: According to the book of Genesis, who committed the first murder?

_____

Or: According to Islam, who was the last prophet in Islam.

_____

17. **Either**: Why is river Jordan an important place in the Christian faith?

_____

Or: Why is Madina an important place in Islam?

_____

18. **Either**: A part from Joshua, name any other Israelite leader who reached the Promised Land from Egypt

_____

Or: A part from Fatuma, name any other daughter of prophet Muhammad.

_____

19. **Either**: Give one way Jesus showed his love for man kind.

_____

Or: Give one way prophet Muhammad showed his love to his followers.

_____

20. **Either**: Mention the last book in the Bible.

_____

Or: Mention the last divine book in Islam.

_____

SECTION B.

21. **Either**: (a) On which day do Christians celebrate the resurrection of Jesus Christ?

_____

(b) Mention three things that happened when Jesus died on the cross.

(i) _____

(ii) _____

(iii) _____

Or: (a) Which celebration marks the end of the month of Ramadhan?

_____

(b) Mention three ways Moslems are supposed to behave in the month of Ramadhan.

(i) _____

(ii) _____

(iii) _____

22. **Either:** (a) What does the word 'Gospel' mean?

_____

(b) Write any three Gospel books in the Bible.

(i) _____

(ii) _____

(iii) _____

Or: (a) Which book was revealed to prophet Musa?

_____

(b) Mention any three other prophets, in Islam, who received divine books.

(i) _____

(ii) _____

(iii) _____

23. **Either:** Why are the following days remembered in Christianity?

(a) Pentecost day:

_____

(b) Palm Sunday:

_____

(c) East Sunday:

_____

(d) Ash Wednesday:

_____

Or: Why are the following persons remembered in Islam?

(i) Halima

_____

(ii) Abu Mutalib

_____

(iii) Khadijah

_____

(iv) Amina

_____

24. **Either:** (a) State two ways the Bible is important to Christians.

(i) _____

(ii) _____

(b) How do Christians communicate to God?

(i) _____

(ii) _____

Or: (a) State two ways the Qur'an is important to Muslims.

(i) _____

(ii) _____

(b) Mention any first two people to accept prophet Muhammad's message.

(i) _____

(ii) _____

25. **Either:** (a) Mention any two qualities of a good Christian leader.

(i) _____

(ii) _____

(b) Give two examples of good leaders in the Bible.

(i) _____

(ii) _____

Or: (a) Mention any two qualities of good Muslim leader.

(i) _____

(ii) _____

(b) Name any two leaders in the Muslim community.

(i) _____

(ii) _____

26. Either: (a) Name the prophet who preached to prepare for the coming of Jesus Christ.

_____

(b) Name any two other prophets who preached about the coming of Jesus Christ.

(i) _____

(ii) _____

(b) What lesson do we learn from Jesus' act of washing the feet of apostles?

_____

Or: (a) Who is a convert?

_____

(b) Name any first two Muslims converts.

(i) _____

(ii) _____

(c) Give one lesson learnt from early Moslem converts.

_____

27. **Either**: (a) Name the angel who announced the birth of Jesus to the virgin Mary.

_____

(b) Where was Jesus born?

_____

(c) Why did Mary and Joseph escape to Egypt with baby Jesus?

_____

(d) What term refers to the three wise men who came to see baby Jesus?

_____

Or: (a) Name the angel who delivered Allah's message to prophet Muhammad

_____

(b) Who was the foster mother of prophet Muhammad?

_____

(c) Why was prophet Muhammad disliked by the people of Makkah?

_____

(d) Why was prophet Muhammad unable to see his father?

_____

28. **Either**: (a) What is a parable?

_____

_____

(b) Name any two parables used by Jesus in His teachings.

(i) _____

(ii) _____

(c) Give one reason why Jesus used parables when preaching to His followers.

_____

Or: (a) What is ablution?

_____

_____

(b) Mention two things that can spoil ablution.

(i) _____

(ii) _____

(c) Mention one condition for prayer.

_____

29. **Either**: (a) Who was the wife of Abraham?

_____

(b) What is the meaning of the name 'Isaac'?

_____

(c) Mention two ways Abraham showed his faith to God.

(i) _____

(ii) _____

Or: What is shahadah?

_____

_____

(b) How many parts does Shahadah have?

_____

(c) Mention two groups of people who are not supposed to read the Qu'ran.

(i) _____

(ii) _____

30. **Either**: What is "Exodus?

_____

_____

(b) Give three problems the Israelites faced during the Exodus?

(i) _____

(ii) _____

(iii) _____

Or:(a) Name the prophet who built the Kaabah.

_____

(b) Where do all Muslims face during prayer?

_____

(c) Name any two committed messengers of Allah.

(i) _____

(ii) _____

31. Either: (a) Why do people pray to God?

_____

(b) Which prayer did Jesus teach his disciples?

_____

(c) Mention two things Christians ask for in the prayer taught Jesus.

(i) _____

(ii) _____

Or: (a) Why do Muslims pray to Allah?

_____

(b) Which special prayer do Muslims perform on Friday?

_____

(c) Mention two things that can spoil/ nullify salat (prayer).

(i) _____

(ii) _____

32. **Either**: (a) Who betrayed Jesus?

_____

(b) On which mountain was Jesus crucified?

_____

(c) Name any two apostles who were with Jesus at the garden of Gethsemane.

(i) _____

(ii) _____

Or: (a) Who is an Imaam?

_____

(b) State one duty of an Imaam.

_____

(c) Mention any two sources of Allah's words.

(i) _____

(ii) _____

33. **Either**: **" I am going to send a flood on the earth to destroy every being".**

(a) Who said the above words?

_____

(b) To whom were the above words said?

_____

(c) Name two people who survived the flood.

(i) _____

(ii) _____

Or: "No prayer of a grown up girl is accepted by Allah, unless with a veil "

(a) Who said the above words?

_____

(b) To whom were the above words said?

_____

(c) Give two reasons for proper dressing during prayer in Islam.

(i) _____

(ii) _____

34. Either: (a) Name the person who baptized Jesus.

_____

(b) State three qualities of a true Christian.

(i) _____

(ii) _____

(iii) _____

Or: (a) What is meant by the word 'surat' in Islam?

_____

(b) According to prophet Muhammad's teachings, write three things that can build good relationships.

(i) _____

(ii) _____

(iii) _____

35. **Both:**: (a) Give two similarities between Christianity and Islam

(i) _____

(ii) _____

(b) Give two differences between Christianity and Islam

(i) _____

_____

(ii) _____

_____

Kabojja Junior School
P.5 Term I Holiday Work 2020 (Set I)
Integrated Science

Name: _____ Stream _____

Section A

1. Give one use of feathers to a bird.

_____

2. Why is it important to wash a toothbrush after use?

_____

3. State the cause kwashiorkor.

_____

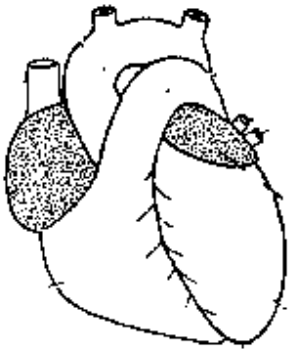

Study the diagram and answer questions 4 and 5.

4. Name the organ shown in the diagram.

_____

5. Mention the function of the organ above in our bodies.

_____

6. Give one way of controlling mosquitoes at the larva stage.

_____

7. Which gas does a germinating seed need?

_____

8. Mention one animal that poisons people when it is defending itself.

_____

9. Why is the use of polythene bags as a form of latrines discouraged?

_____

10. How are gills of a fish similar to spiracles of an insect?

_____

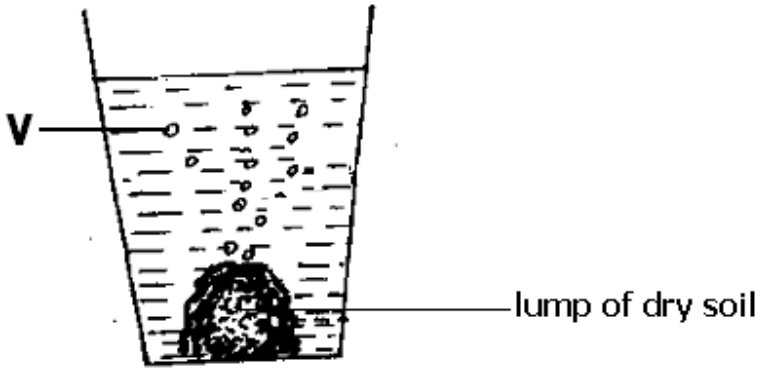

Study the experiment below and answer question 10 and 11.

10. Name part marked V.

_____

11. What does the experiment prove about soil?

_____

12. State one way a family can promote good health care among its members.

_____

13. Mention one way HIV is spread among people.

_____

14. What are transparent objects?

_____

15. In which part of the alimentary canal of a bird is food crushed into smaller particles?

_____

16. What happens to ice when it is placed in a hot saucepan?

_____

17. Which form of energy enables us to see?

_____

18. In which facility are chicks below two weeks kept?

_____

19. State one way of promoting the cleanliness of our bodies.

_____

20 State one danger of living in a dirty environment.

_____

21 Name one exotic breed of rabbits.

_____

22. Give one way of controlling rats in our homes.

_____

23. What is a weed?

_____

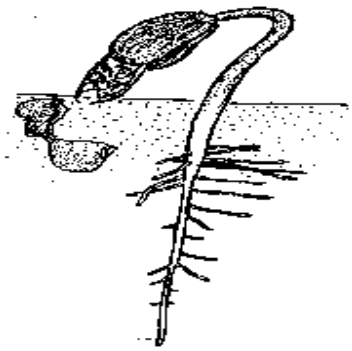

Below is a germinating seed. Use it to answer questions 24 and 25.

24. What type germination does the above seed undergo?

_____

25. Name the root system the seedling will develop after germination?

_____

26. Why are people encouraged to take children under five years of age for immunization?

_____

27. Give one practice that can improve food production in villages.

_____

28. What is pollination?

_____

29. Name one item used for the disposal of waste materials in a home.

_____

30. Name the parasite commonly found on bodies of dirty people.

_____

31. How do animals benefit from plants during photosynthesis?

_____

32. Give one example of a vegetable crop.

_____

Given the following list: **housefly, stone, rabbit and plant.**

33. Which item in the above list is different from others?

_____

34. Give a reason for your answer in (33) above.

_____

35. How is a tsetse fly dangerous to our health?

_____

36. What injury is caused by hot milk?

_____

37. State one danger of eating sweets and cakes regularly.

_____

38. Give one importance of leaves to a plant.

_____

39. What is a pen in poultry keeping?

_____

40. Give one importance of a school garden.

_____

Section B

41(a) What is poultry?

_____

(b) What type of chicken do farmers keep for the following purpose?

(i) producing eggs and meat

_____

(ii) producing eggs

_____

(c) Mention one exotic breed of chicken.

_____

42(a) Give one use of water in a community.

_____

(b) State two ways water sources can be contaminated by people.

(i) _____

(ii) _____

(c) Mention one way water can be made safe for drinking.

_____

43.

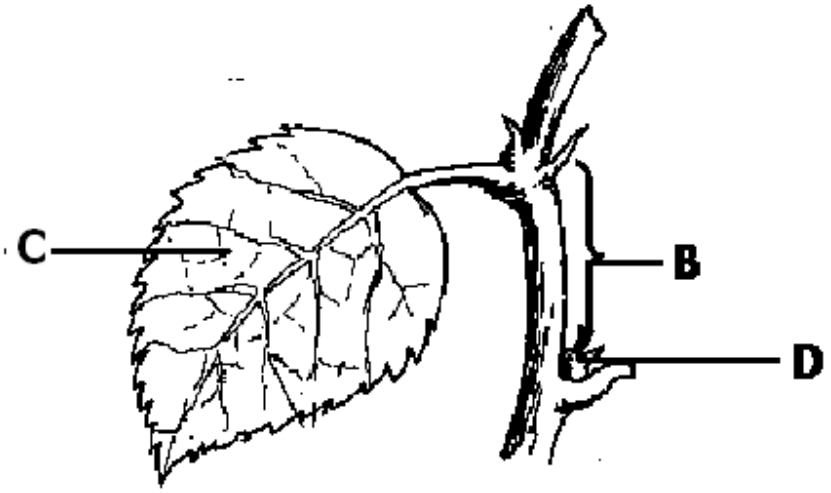

Below is a diagram of a part of a plant. Use it to answer the questions that follow.

(a) Name part Marked B.

_____

(b) How is part B useful to a plant.

_____

(c) Why is it important for part C to remain green?

_____

(d) Mention one part of a plant that can develop from part D.

_____

44(a) Which type of worms can be prevented through the following:

(i) wearing shoes

_____

(ii) eating well cooked meat

_____

(b) State one way worms affect human health.

_____

(c) Apart from wearing shoes and cooking meat properly, give one other way of preventing worm infestation.

_____

45.

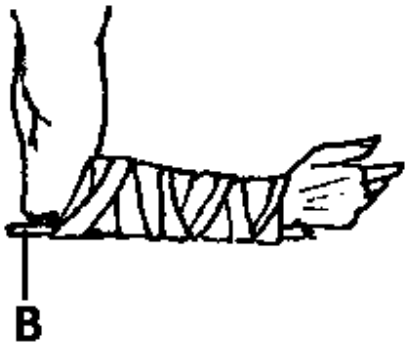

Study the diagram below and answer the questions that follow.

(a) What type of injury is shown above?

_____

(b) Mention one possible cause of the above injury.

_____

(c) How is the structure marked B important while giving first aid to a casualty affected with such an injury?

_____

(d) State one way the above injury can be prevented.

_____

46(a) What is the main source of light energy?

_____

(b) Name the body organ that responds to sound energy.

_____

(c) How is electricity dangerous to the users?

_____

(d) State one way wind is useful to a crop farmer.

_____

47(a) What is soil erosion?

_____

(b) Name the layer of soil mostly affected by erosion.

_____

(c) Mention two ways of controlling soil erosion.

(i) _____

(ii) _____

48.

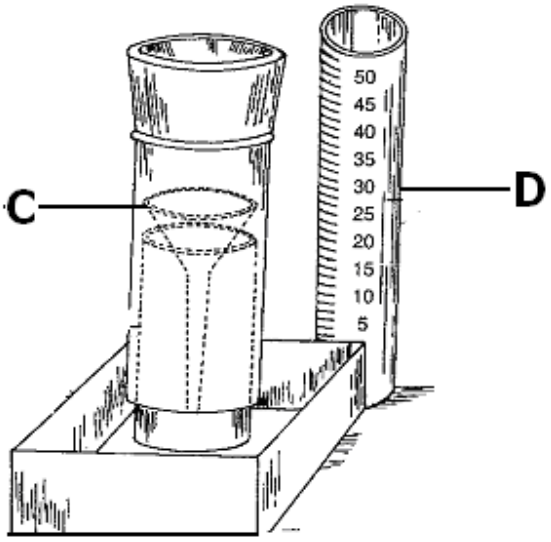

Study the diagram and answer the questions about it.

(a) Name the instrument shown in the above diagram.

_____

(b) What element of weather is measured by the above instrument?

:_____

(c) Name part C of the instrument.

_____

(d) How is part D important when using the instrument?

_____

49(a) What is mulching?

_____

(b) State one importance of crop rotation in crop growing.

_____

(c) Mention one way farmers can ensure proper spacing of crops in the garden.

_____

(d) Give one use of a wheelbarrow on a crop farm.

_____

50(a) Why to farmers harvest cereal crops in the dry season?

_____

(b) State one method farmers use to preserve harvested crops.

_____

(c) Name one storage facility for cereal crops.

_____

(d) Name one pest that destroys crops under storage.

_____

51.

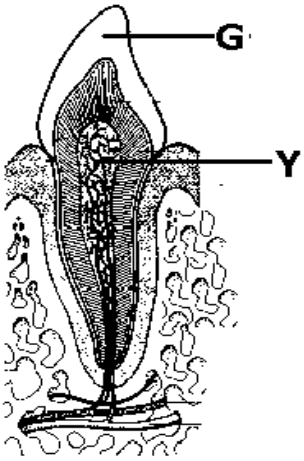

The diagram shows a human tooth. Use it to answer the questions that follow.

(a) Name the type of tooth shown in the diagram.

_____

(b) How is the tooth above important during food digestion?

_____

(c) What mineral is necessary for proper development of part marked G?

_____

(d) Name part marked Y?

_____

52(a) Mention one advantage of using free- range system of poultry keeping.

_____

(b) How is battery cage system a disadvantage?

_____

(c) State one cause of egg eating in layers.

_____

(d) Suggest one way of controlling vices in poultry.

_____

53(a) State one cause of dehydration in human bodies.

_____

(b) Give one effect of dehydration of a human body.

_____

(c) Name any two things needed in making ORS.

(i) _____

(ii) _____

54.

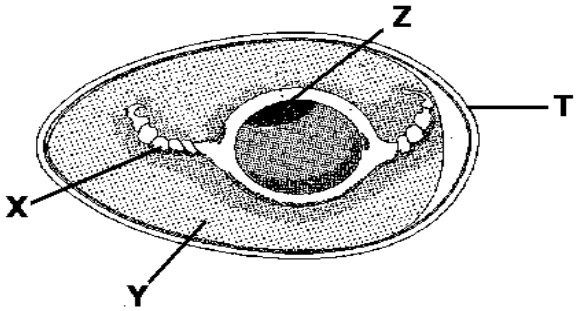

The diagram below is of an egg. Use it to answer the questions that follow.

(a) Why wouldn't it be necessary to incubate an unfertilized egg?

_____

(b) Name part marked T.

_____

(c) How is part X important in the egg?

_____

(d) Give one thing that a fertilized egg needs to hatch into a chick.

_____

55(a) Give one example of a mineral salt needed in a human body.

_____

(b) Mention one importance of vitamins in our bodies.

_____

(c) Why do children under five years need a lot of proteins?

_____

(d) What class of food gives our bodies energy?

_____

Kabojja Junior School
P.5 Term I Holiday Work 2020 (Set I)
Social Studies
Time allowed: 2 hours 15 minutes

Name: _____ **Stream**: _____

Section A

1 A P. 5 boy was going to school in the morning and his shadow was on his lef. To which direction was he going?

_____

2 Give one importance of land to the people living in a community.

_____

3 How does river Nile contribute to the economic development of East Africa?

_____

4 Why do people of Kapchorwa rear donkeys?

_____

5 Why did Sir. Winston Churchill call Uganda the Pearl of Africa?

_____

6 What means of transport is suitable for transporting fish overseas?

_____

7 Which physical feature covers most parts of Uganda?.

_____

8 Mention one social need of people living in a community.

_____

9 State one effect of the rotation of the earth.

_____

10. How is a scale important on a map?

_____

11. State one cause of road accidents in Uganda.

_____

12. Name one Crater Lake in Uganda.

_____

13. What is "**a landlocked country**"?

_____

_____

14. Name one country in East Africa that is not crossed by the equator..

_____

15. Identify one use of a compass.

_____

16. Apart from keeping our money safe, state one other use of a commercial bank.

_____

17. What is an estuary?

_____

_____

18. How are longitudes and latitudes important to a map-reader?

_____

19. Draw a map symbol for a waterfall in the space provided below.

20. Which cash crop is used in the production of textiles?

_____

21. Give one reason why people drain swamps.

_____

22. Name the swampiest lake in Uganda.

_____

23. Identify one cause of street children in Kampala City.

_____

24. Give one way wetlands are important to people.

_____

25. How do most people in hilly areas control soil erosion?

_____

26. Give the major cause of the migration of the Nilotics from Southern Sudan.

_____

27. Mention one month when the sun is overhead the equator.

_____

28. Mention one product from livestock farming.

_____

29. What event marked the beginning of the middle stone age?

_____

30. Mention one natural disaster that results in the displacement of people.

_____

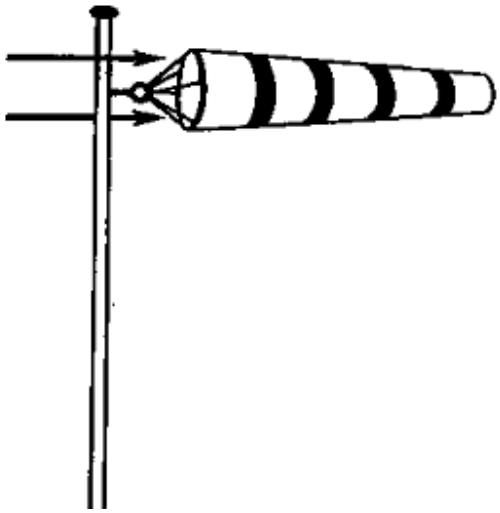

Use the diagram given below to answer questions 31 – 32.

31. Name the instrument shown above.

_____

32. Give the use of the above instrument.

_____

33. Who is the newly appointed minister for Finance, Planning and Economic development?

_____

34. Why did H.M. Stanley call Mt. Rwenzori the Mountains of the Moon?

_____

35.

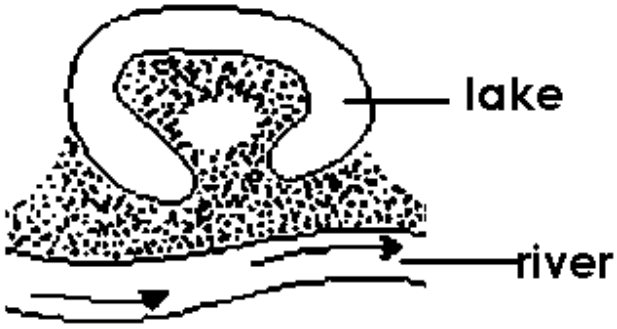

Identify the type of lake shown below.

_____

36. Which type of electricity is generated by running water?

_____

37. Which country lies in southwestern Uganda?

_____

38. Identify one problem faced by a landlocked country.

_____

39. Which part of river Nile flows from lake Victoria to lake Kyoga?

_____

40. What is a river tributary?

_____

_____

SECTION B

41(a) Name the commonest type of fish caught in Uganda.

_____

(b) Give one method used in catching fish.

_____

(c) How do most people in Uganda preserve fish?

_____

(d) State one danger of fish smoking to vegetation.

_____

42(a) State one reason why only a few people read newspapers.

_____

(b) How are radios important to farmers?

_____

(c) Mention one communication device that can be used to access internet services.

_____

(d) How are modern means of communication better than traditional means of communication?

_____

_____

43.

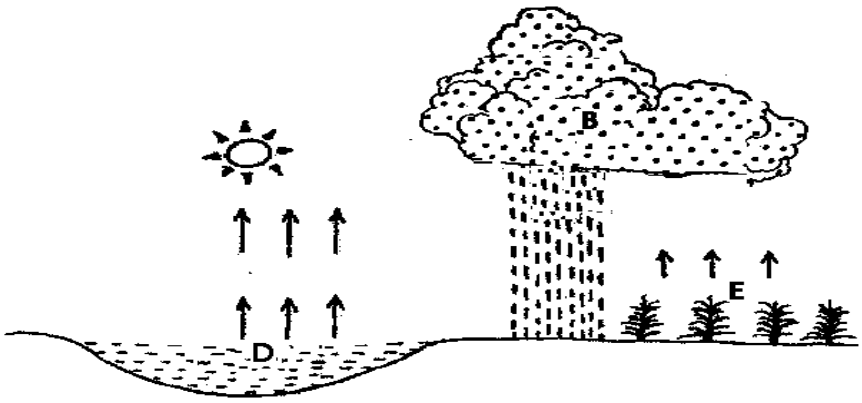

Study the diagram below and answer question 43.

(a) Name the type of rainfall shown in the diagram above.

_____

(b) How does the feature marked D contribute to the formation of the above type of rainfall?

_____

(c) What process is marked by letter E?

_____

(d) By what process are clouds marked B formed?

_____

44(a) How is Mt. Rwenzori different from Mt. Elgon in terms of formation?

_____

_____

(b) Why are slopes of volcanic mountains densely populated?

_____

_____

(c) Which mountain peak in Uganda is covered with snow?

_____

(d) Mention one crop that does well on the slopes of Mt. Elgon.

_____

45.

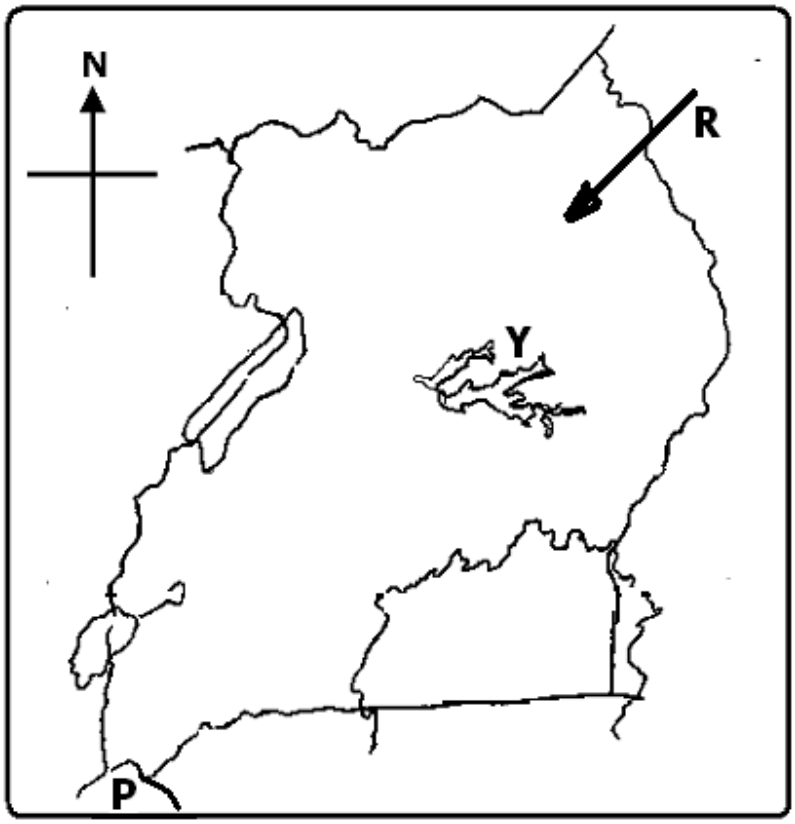

Study the map below and answer questions 45..

(a) How is country marked P similar to Uganda in terms of location?

_____

(b) Draw the equator on the above map.

(c) Why is it difficult to carry out water transport on lake marked Y?

_____

(d) Mention the ethnic group that entered Uganda through route marked R.

_____

46(a) What is weather?

_____

_____

(b) Which people carry out weather forecasting?

_____

(c) Which type of rain is received in forested areas?

_____

(d) Mention one importance of forests to a community.

_____

47(a) By what process was the rift valley formed?

_____

(b) Give one way rift valley lakes are similar.

_____

(c) What name is given to the steep sides of a rift valley?

_____

(d) Why do most rift valley lakes have salty water?

_____

48(a) Mention one way of promoting law and order in a school.

_____

(b) State one cause of insecurity in a community.

_____

(c) Give two ways the police maintains law and order.

(i) _____

(ii) _____

49(a) Name one tool the early man used for hunting.

_____

(b) Give one way the discovery of fire improved the early man's way of life.

_____

(c) Apart from hunting, how else did early man get his food.

_____

(e) State one event that enabled man to start living a settled life.

_____

50(a) Give two ways lakes are economically important to people.

(i) _____

(ii) _____

(b) Identify one major factor that hinders navigation on rivers in Uganda.

_____

(c) Which water body joins L. George to L. Edward?

_____

51(a) What is population?

_____

_____

(b) Why do more people prefer to settle in areas with reliable rainfall?

_____

(c) Give one problem faced by people living in densely populated areas.

_____

(d) State one way of controlling population growth.

_____

52(a) Mention two members of a Local Council I Executive Committee?

(i) _____

(ii) _____

(b) State one duty of a Local Council I Executive committee.

_____

(c) Which member of a local council executive committee is in charge of children affairs?

_____

53(a) What is **rural urban migration**?

_____

_____

(b) Give two reasons why people move from villagers to towns.

(i) _____

(ii) _____

(c) Give one problem caused by the movement of people from villages to towns.

_____

54(a) What mixed farming?

_____

_____

(b) Mention two non-traditional cash crops grown in our area.

(i) _____

(ii) _____

(c) Mention one factor that can affect the prices of crops.

_____

55(a) Who represents the central government in a district?

_____

(b) What title is given to the elected leader in a district?

_____

(c) Which official heads educational services in a district?

_____

(d) Which official is the head of civil servants in a district?

_____

"Read Your Notes"