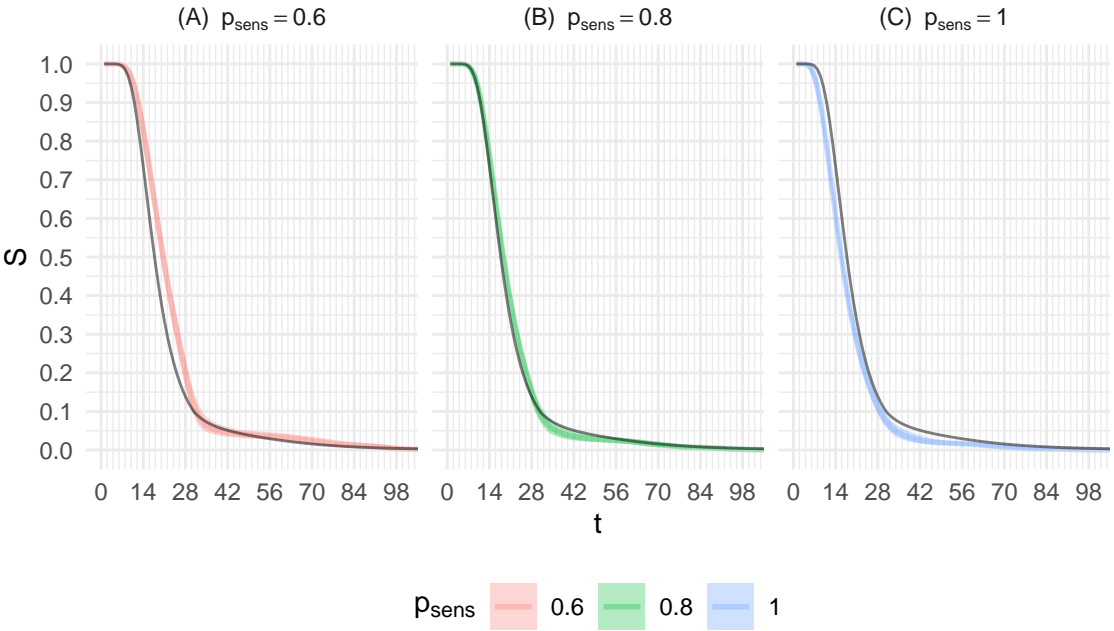
(A) $p_{sens} = 0.6$
(B) $p_{sens} = 0.8$
(C) $p_{sens} = 1$
S
1.0
0.9
0.8
0.7
0.6
0.5
0.4
0.3
0.2
0.1
0.0
0 14 28 42 56 70 84 98
t
p_{sens}
0.6
0.8
1