Q1) Which group has more ball?

A) 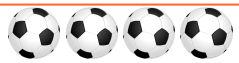

B) 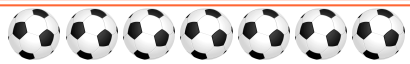

C) neither, they are equal.

Q2) Fill in the table:

	6	7
4		6
6	7	

Q3)

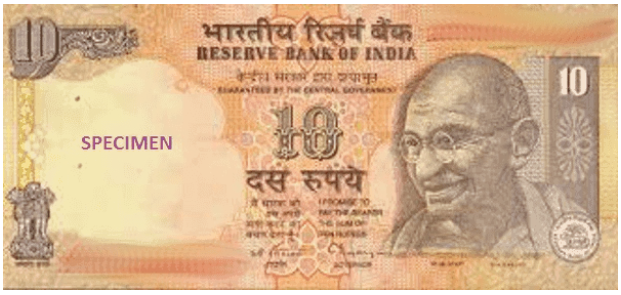

How much is this note worth?

Q4) 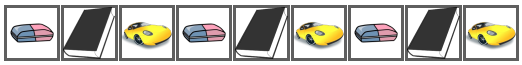

_____

Look at the pattern above. Identify the missing part.

1) 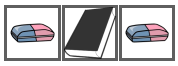

2) 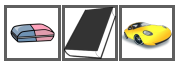

3) 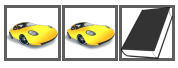

4) 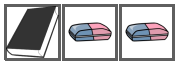

Q5) 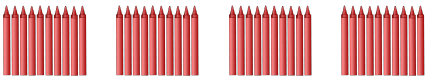

Fill in the blank: The number 40 has _____ groups of 10

Q6) Add 2 numbers (Related addition)

$$\begin{array}{r} 7 \\ +\quad 2 \\ \hline \end{array} \qquad \begin{array}{r} 2 \\ +\quad 7 \\ \hline \end{array}$$

Q7) Shweta had three chocolates. She ate 1. How many chocolates left?

Q8) Rajat had five oranges. He ate 1. How many oranges left?