9 Data Handling

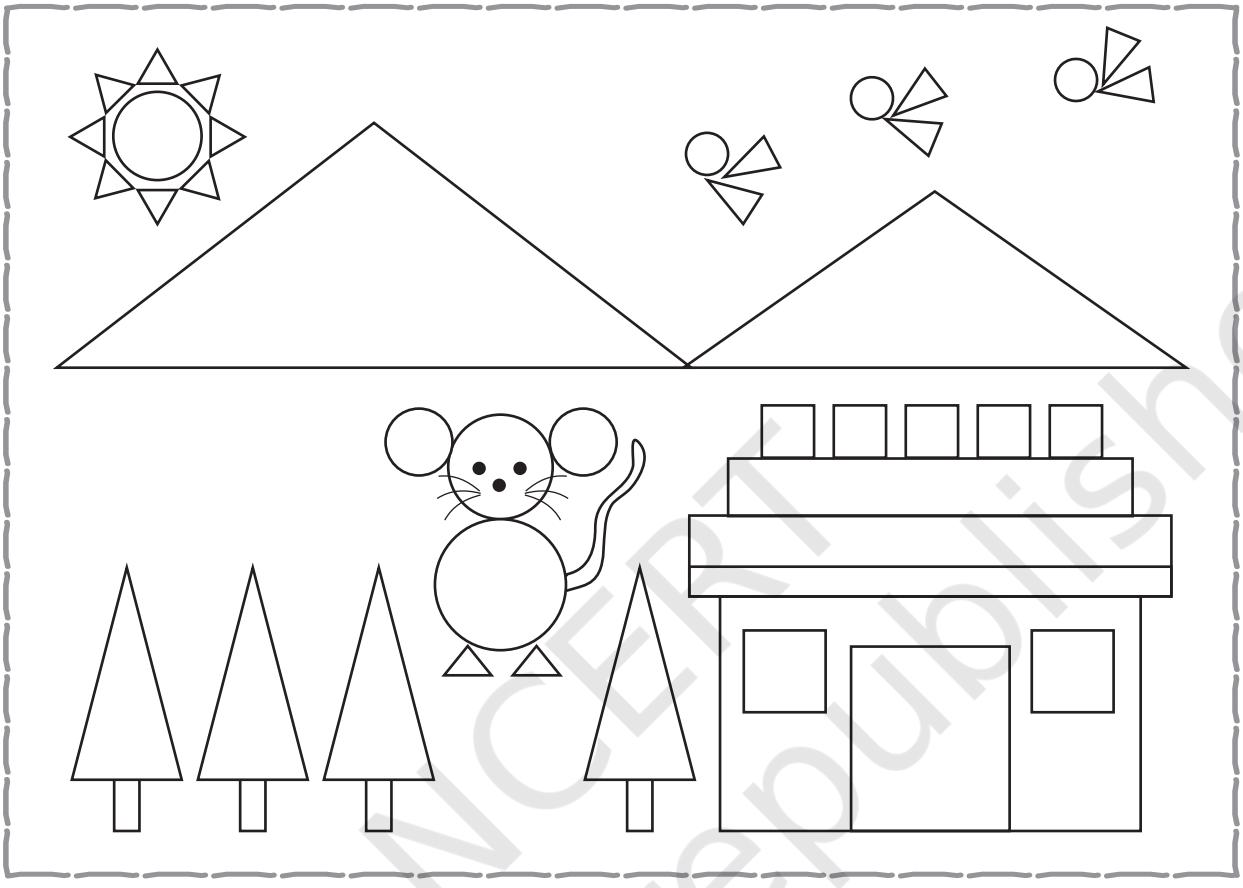

Count the shapes in the above picture.

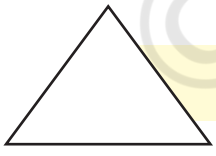

22

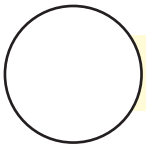

8

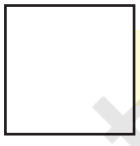

7

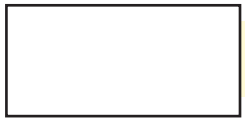

9

Name the shapes

that occurs the most

Triungle

that occurs the least

Square

Teachers Note

Refer to page no. 145 to develop understanding of data handling.

© NCERT not to be republished

These children are friends.
Count the number of letters in each name-word.

Names	Number of letters
S A L M A	5
J O S E P H	6
A R U N	4
C H I N T U	6
G E E T A	5
A S H A	4
S U B B U	5
A H M A D	5
R A V I	4

How many names have four letters 3

How many names have five letters 4

How many names have six letters 2

How many times S comes in all the names taken together 4

How many times A comes in all the names taken together 9

© NCERT not to be republished