1. In rural areas which traffic has right of way?
A. Traffic on the right B. Traffic on the left C. Traffic first to the junction

2. How far from a corner must you park a vehicle?
A. 7m B. 7.5m C. 5m

3. When a red robot has an illuminated arrow pointing upwards?
A. Proceed disregarding the red robot B. Proceed as you have right of way
C. You may proceed going straight ahead

4. Speed limit in urban areas is?
A. 40km/h B.80km/h C. 60km/h

5. 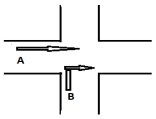

Which car gives right of way?
A. Car A B. Car B

6. 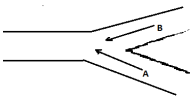

Who gives right of way/stops?
A. Car B B. Car A

7. 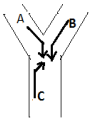

Who gives right of way?
A. Car C B. Car A C. Car B

8. 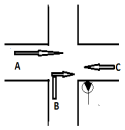

Who has right of way?
A. Car A B. Car C B. Car B

9. Involved in a serious accident?
A. Report to the police within 24 hours B. Ignore it
C. Report to the hospital

10. Reflections on the sides of a bus?
A. White B. Yellow C. Red

11. Double continuous lines on my right side?
A. May not straddle to the left B. May straddle only when overtaking slow moving traffic
C. May not straddle it at all

12. At 90km/h my cars length is?
A. 4 cars B. 5 cars C. 6 cars

13. 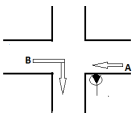

Who has right of way?
A. Car B B. Car A

14. Symbol for danger warning sign is?

Edit with WPS Office

A. A triangle B. Circle C. A rectangle

15. Lay-by sign is coloured in which colour?
A. Red B. Blue C. Green

16. Dipping of lights at night is done?
A. Following other traffic B. Being followed C. Giving way to oncoming traffic

17. When would one straddle broken yellow lines running along the side of a road outside town?
A. Overtaking slow moving traffic B. Overtaking traffic turning right
C. Overtaking animal drawn wagon

18. At narrow bridges consider?
A. Length B. Width C. Height

19. 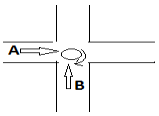

Which car goes last?
A. Car A B. Car B

20

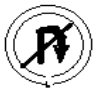

. This sign means?

A. Road closed
B. No Turning in the same road
C. Neither A nor B is correct

21.

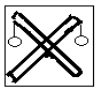

Where would you find the following sign?

A. Approaching rail level crossing
B. When at railway level crossing
C. At railway station

22.

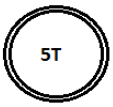

The following sign is associated with?

A. Weight
B. Width
C. Weigh bridges

23. Ambulances have right of way when?
A. Approaching robots always B. Heading for service
C. Sounding their sirens or emergence lights

24. At 4 cars length speed is?
A. 60km/h B. 75km/h C. 90km/h

25. At an intersection with two (2) lanes, going straight you travel in which lane?
A. Left lane B. Right lane

Edit with WPS Office