Written problem

Written problem

a)

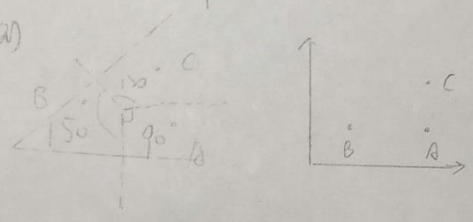

b)

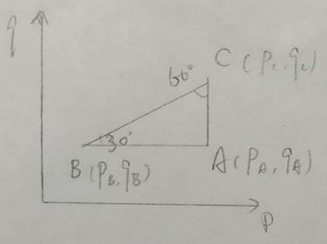

c)

sourse: $(p_s, q_s) = (0,0)$

$$E(x,y) = R(p,q) = \frac{1}{\sqrt{p^2+q^2+1}}$$

$\because \Sigma A = 1 \quad \therefore \underline{P_A = q_A = 0}$

and $\because q_B = q_A = 0$

$$\Sigma_B = \frac{1}{\sqrt{P_B^2+q_B^2+1}} = \frac{1}{\sqrt{5}} \qquad \therefore \underline{P_B = -2}$$

and $P_C = P_A = 0$

and $AC = \frac{\sqrt{3}}{3} AB = \frac{\sqrt{3}}{3}(P_A - P_B) = \frac{2}{3}\sqrt{3}$

$$\therefore \underline{q_c = q_A + AC = 0 + \frac{2}{3}\sqrt{3} = \frac{2}{3}\sqrt{3}}$$

$$\therefore E_c = \frac{1}{\sqrt{P_c^2+q_c^2+1}} = \frac{1}{\sqrt{0+(\frac{2}{3}\sqrt{3})^2+1}} = \frac{\sqrt{21}}{7}$$

Computer Problem:

1. deriving the normal

$$z = z_0 + \sqrt{r^2 - (x^2+y^2)}$$

$$p = \frac{\partial z}{\partial x} = \frac{-x}{\sqrt{r^2-(x^2+y^2)}} \qquad p^2+q^2+1 = \frac{\cancel{x^2+y^2}+r^2-\cancel{(x^2+y^2)}}{r^2-(x^2+y^2)} = \frac{r^2}{r^2-(x^2+y^2)}$$

$$q = \frac{\partial z}{\partial y} = \frac{-y}{\sqrt{r^2-(x^2+y^2)}}$$

$$N = \frac{(-p, -q, 1)}{\sqrt{p^2+q^2+1}} = \frac{\left(\frac{x}{\sqrt{r^2-(x^2+y^2)}}, \frac{y}{\sqrt{r^2-(x^2+y^2)}}, 1\right)}{\frac{r}{\sqrt{r^2-(x^2+y^2)}}} = \left(\frac{x}{r}, \frac{y}{r}, \frac{\sqrt{r^2-(x^2+y^2)}}{r}\right)$$

2.

effect: S: source of light

m: surface roughness that affects specular reflection

a: weight combining the Lambertian and Specular reflection

r: size of object that can radiance

The images:

1

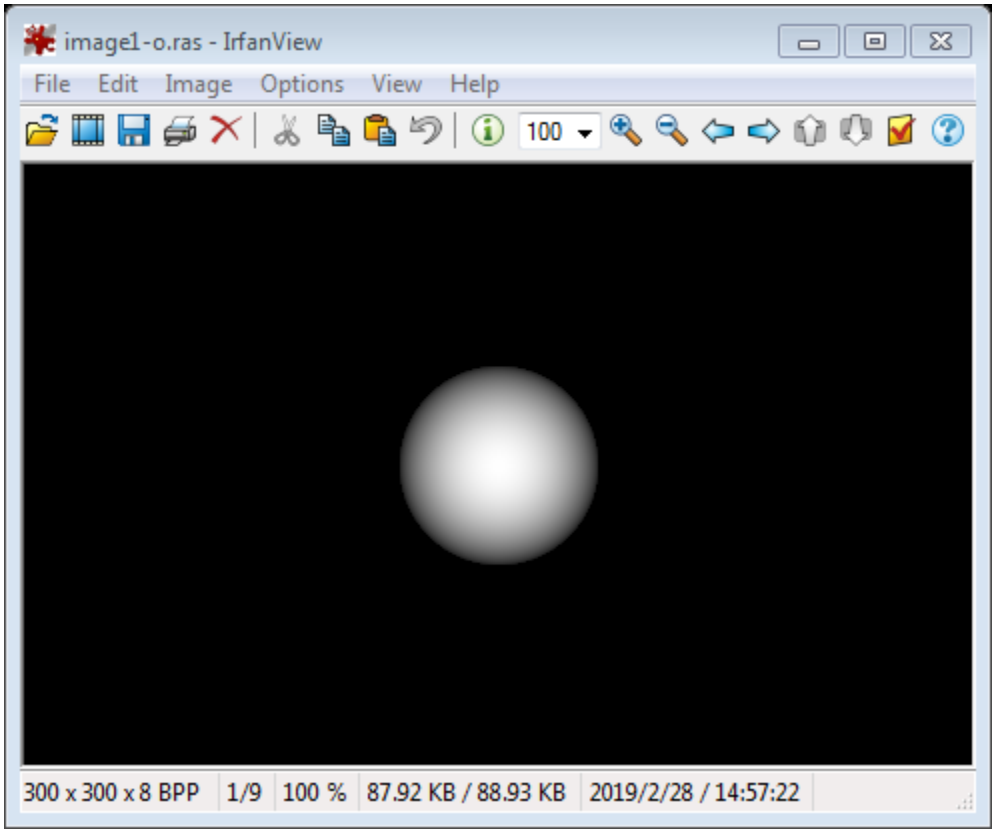
image1-o.ras - IrfanView
File Edit Image Options View Help
100
300 x 300 x 8 BPP 1/9 100 % 87.92 KB / 88.93 KB 2019/2/28 / 14:57:22

2

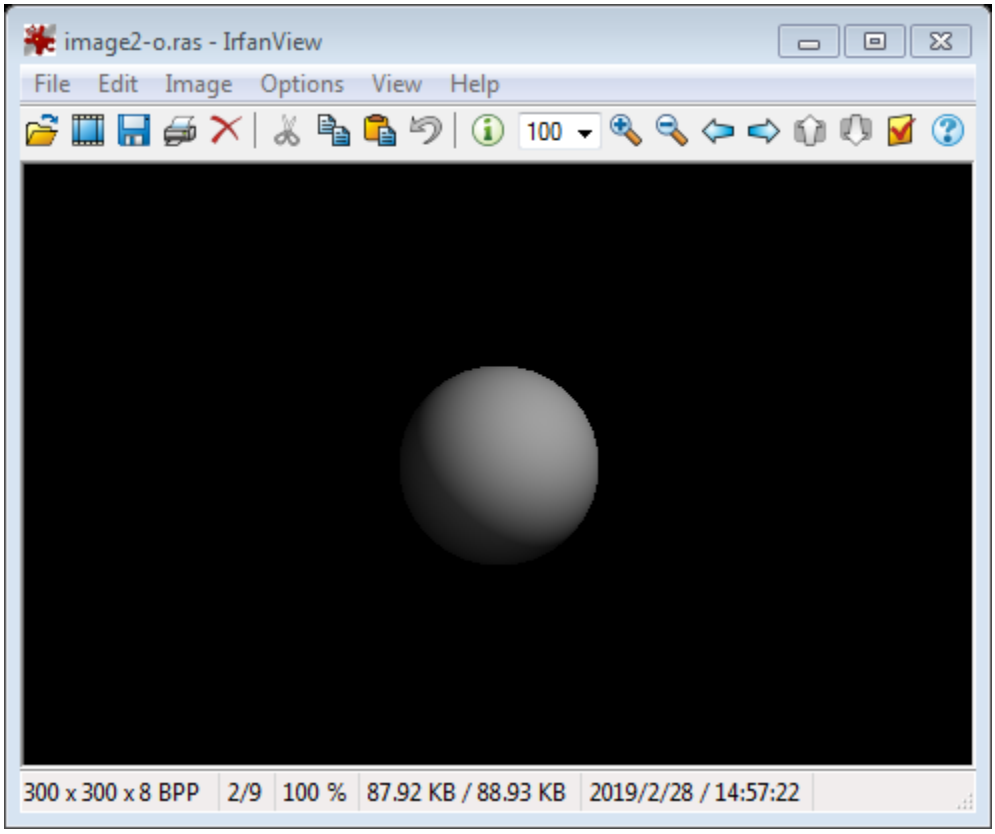
image2-o.ras - IrfanView
File Edit Image Options View Help
100
300 x 300 x 8 BPP 2/9 100 % 87.92 KB / 88.93 KB 2019/2/28 / 14:57:22

3

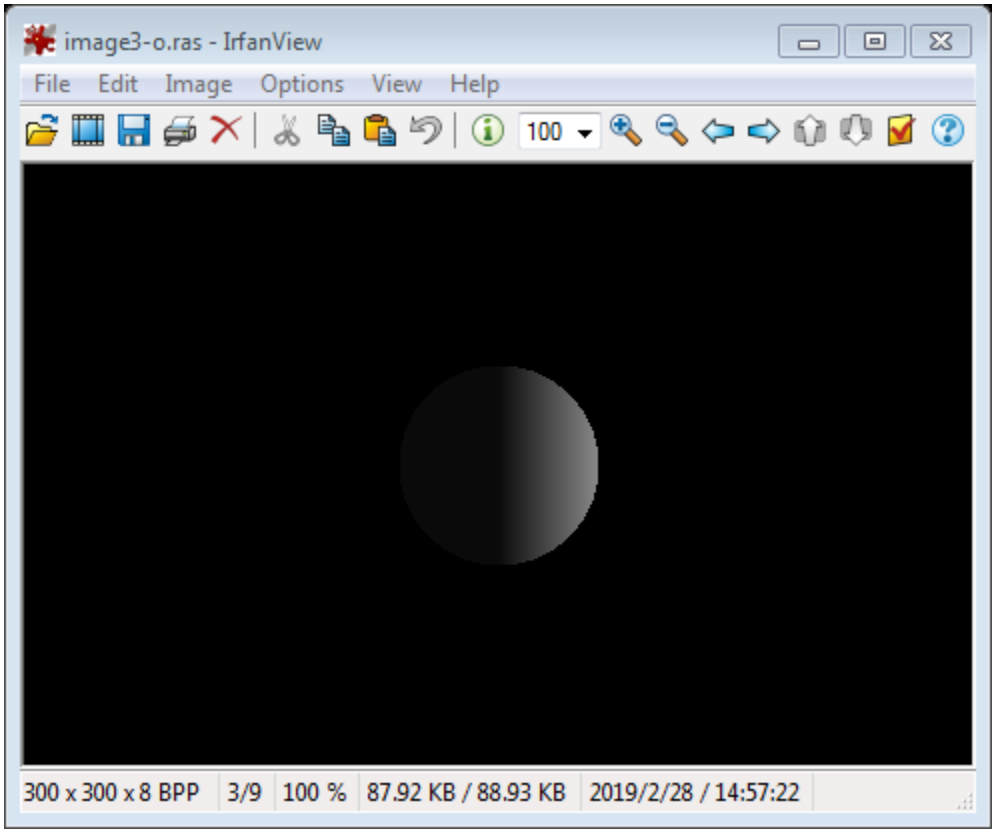
image3-o.ras - IrfanView
File Edit Image Options View Help
100
300 x 300 x 8 BPP 3/9 100 % 87.92 KB / 88.93 KB 2019/2/28 / 14:57:22

4

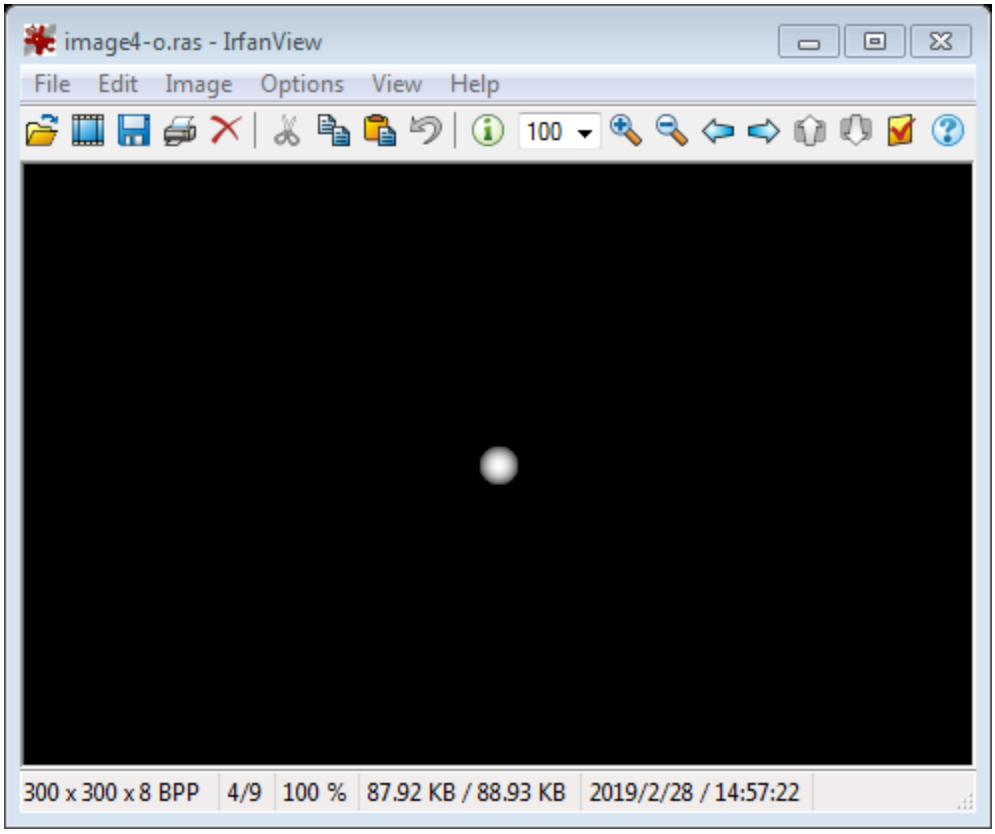
image4-o.ras - IrfanView
File Edit Image Options View Help
100
300 x 300 x 8 BPP 4/9 100 % 87.92 KB / 88.93 KB 2019/2/28 / 14:57:22

5

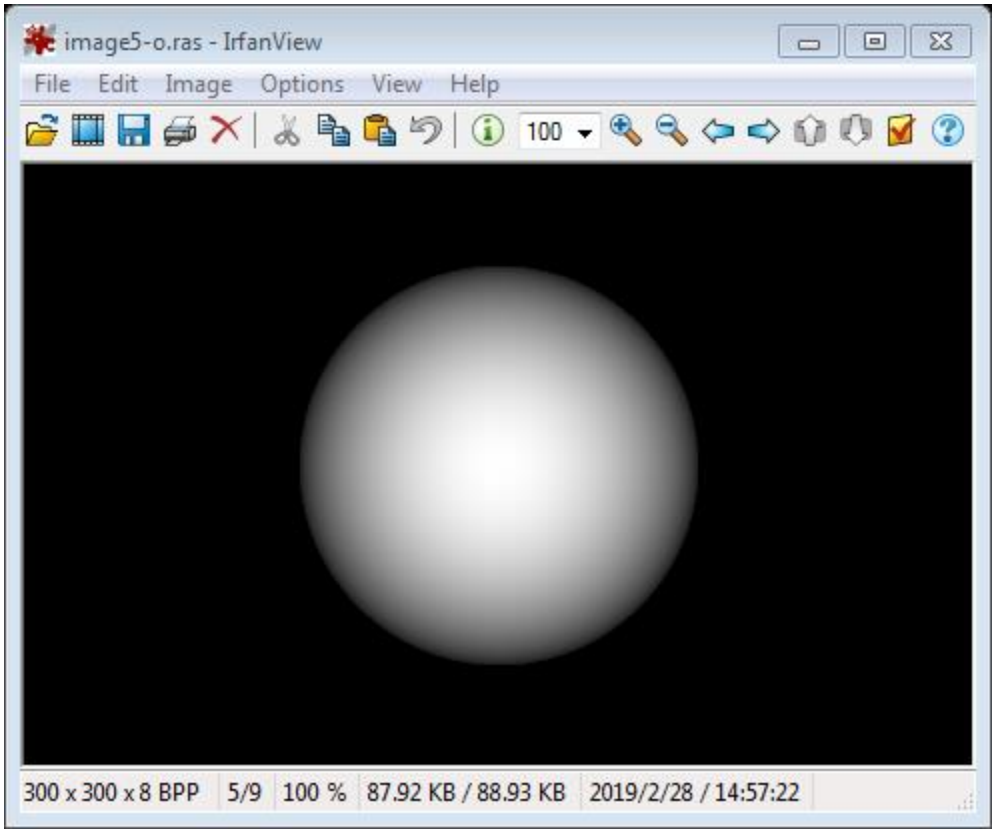
image5-o.ras - IrfanView
File Edit Image Options View Help
100
300 x 300 x 8 BPP 5/9 100 % 87.92 KB / 88.93 KB 2019/2/28 / 14:57:22

6

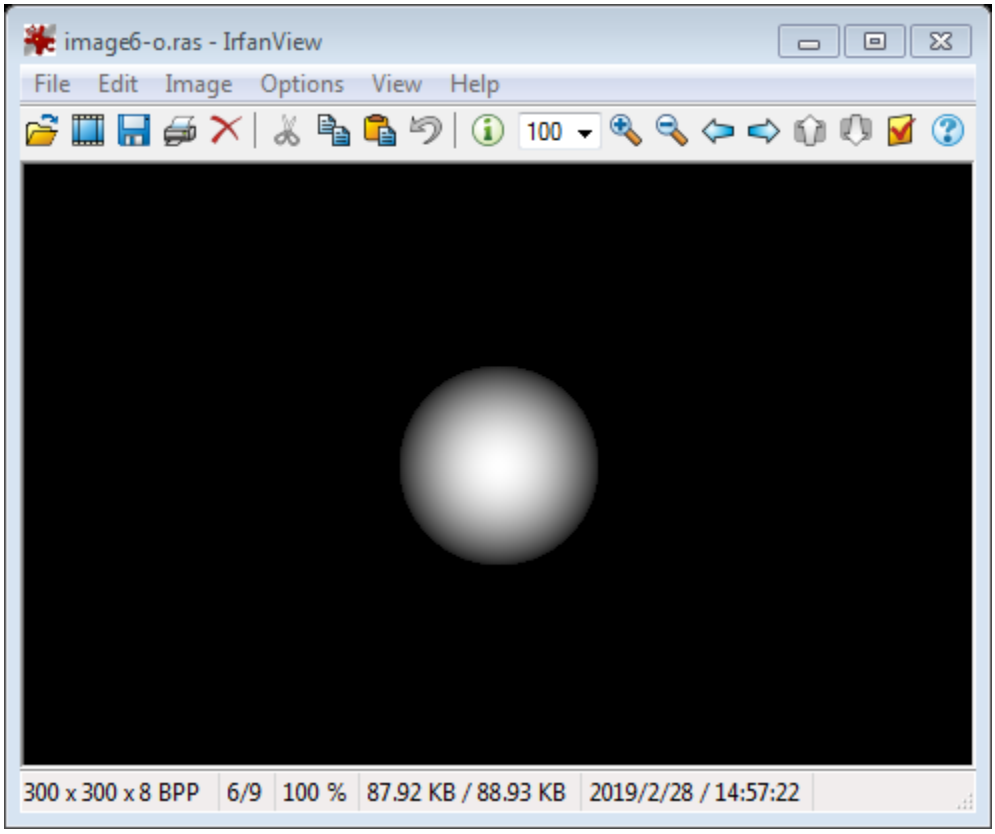
image6-o.ras - IrfanView
File Edit Image Options View Help
100
300 x 300 x 8 BPP 6/9 100 % 87.92 KB / 88.93 KB 2019/2/28 / 14:57:22

7

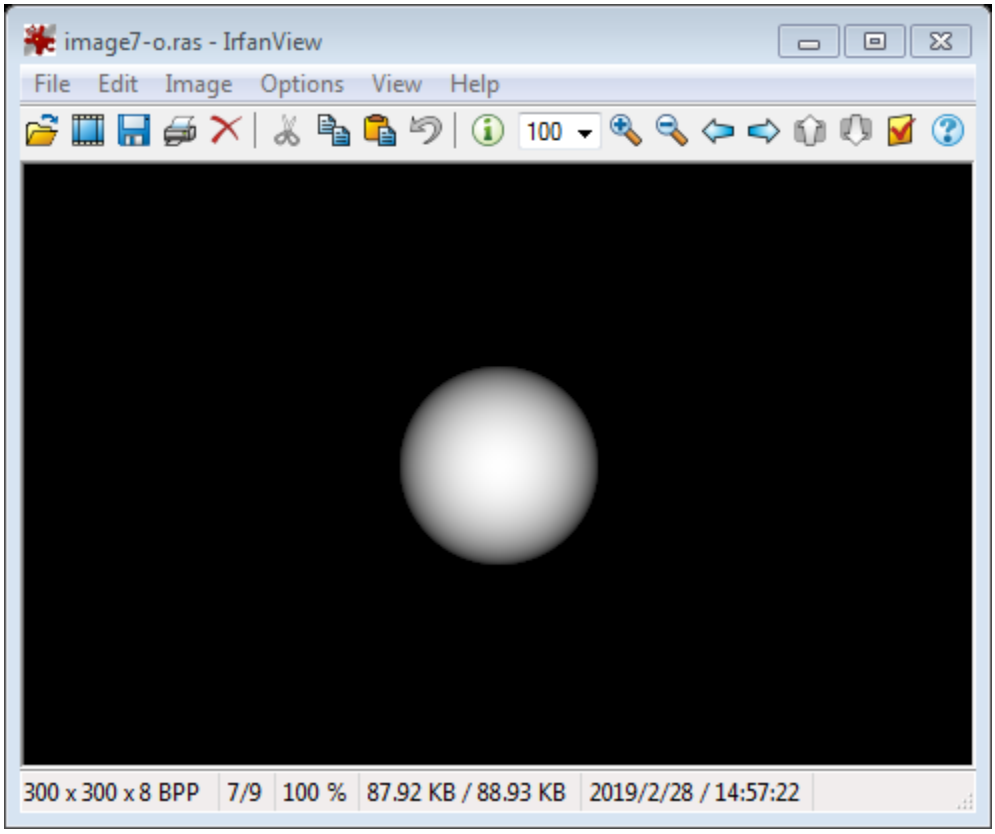
image7-o.ras - IrfanView
File Edit Image Options View Help
100
300 x 300 x 8 BPP 7/9 100 % 87.92 KB / 88.93 KB 2019/2/28 / 14:57:22

8

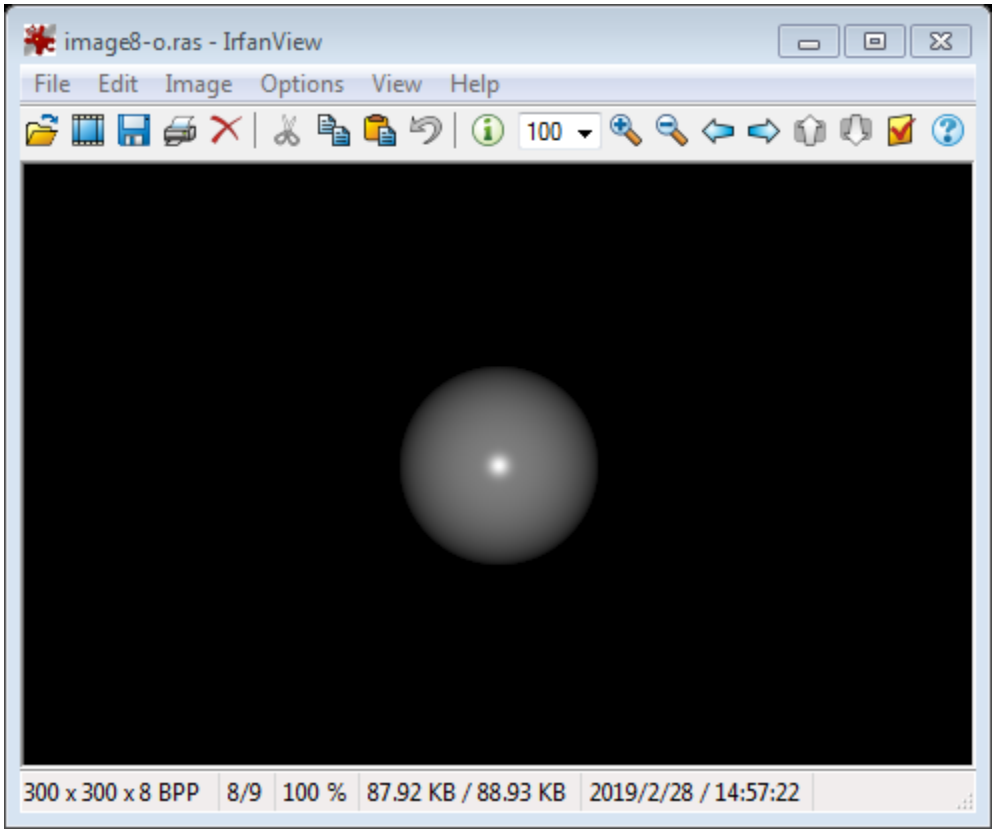
image8-o.ras - IrfanView
File Edit Image Options View Help
100
300 x 300 x 8 BPP 8/9 100 % 87.92 KB / 88.93 KB 2019/2/28 / 14:57:22

9

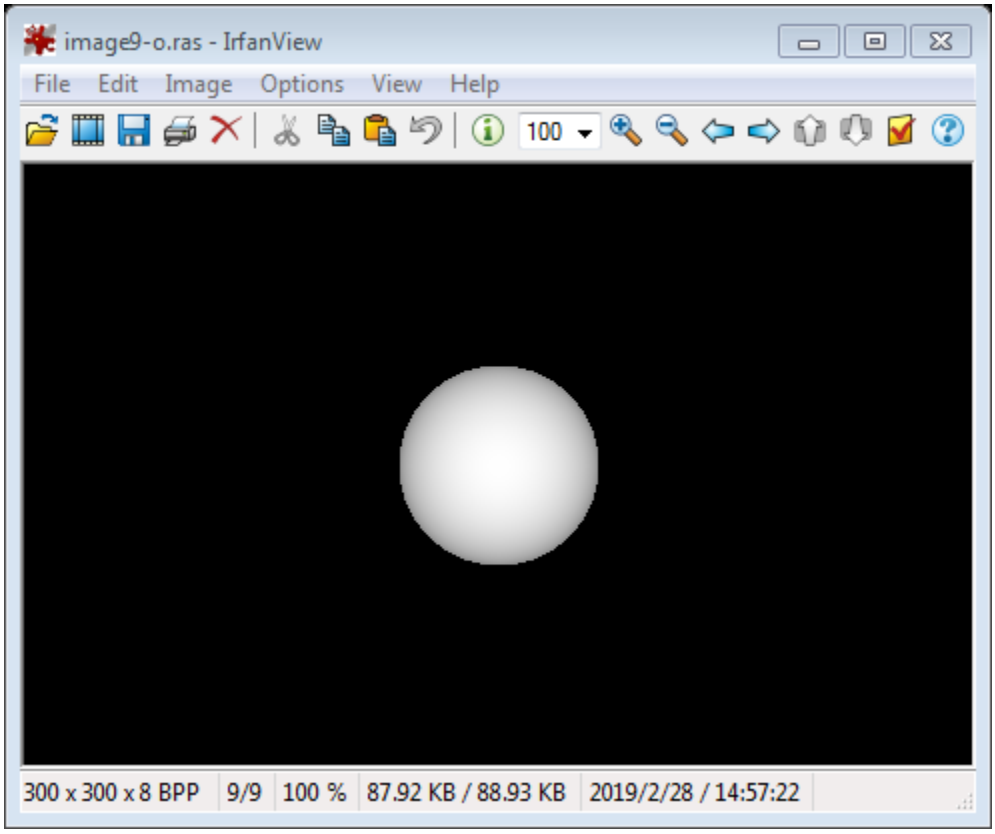
image9-o.ras - IrfanView
File Edit Image Options View Help
100
300 x 300 x 8 BPP
9/9
100 %
87.92 KB / 88.93 KB
2019/2/28 / 14:57:22