7 10以内加法

A 写出正确的算式

1

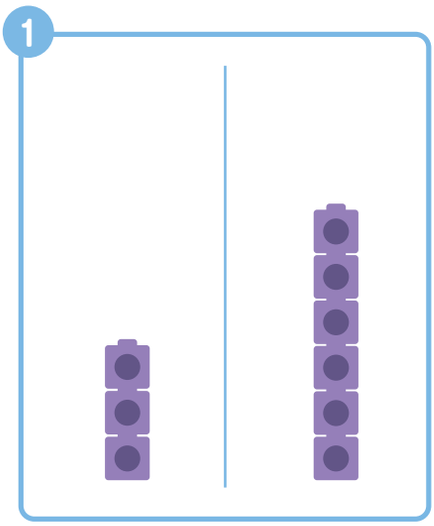

□ + □ = □

3
+ 4
———
□

2

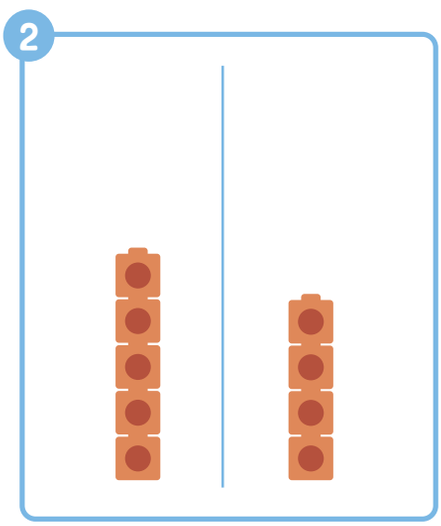

□ + □ = □

□
+ □
———
□

3

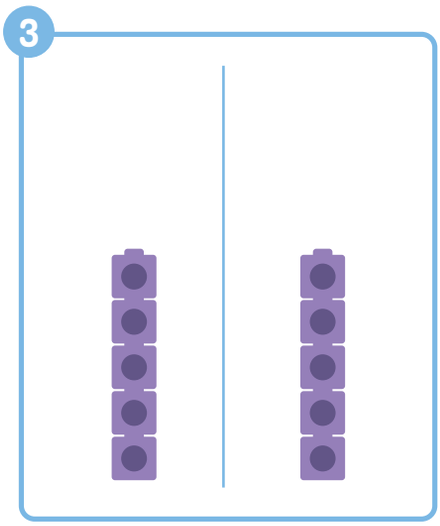

□ + □ = □

□
+ □
———
□

4

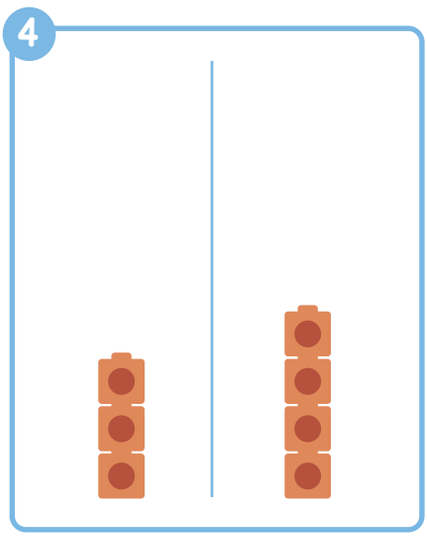

□ + □ = □

+ □
□

5

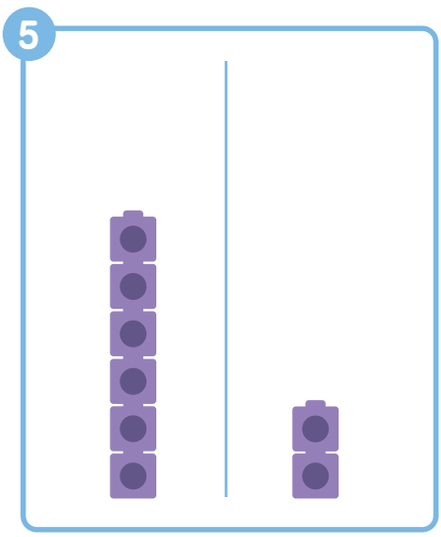

□ + □ = □

+ □
□

6

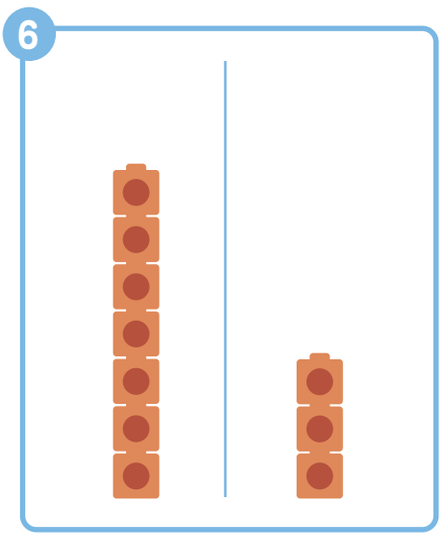

□ + □ = □

+ □
□

B 画上正确数量的 ◯，再填上正确的数字

1

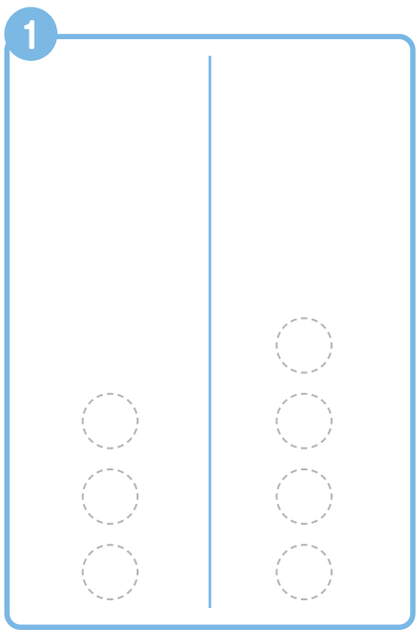

$3 + 4 = \square$

$$\begin{array}{r} 3 \\ +\ 4 \\ \hline \square \end{array}$$

2

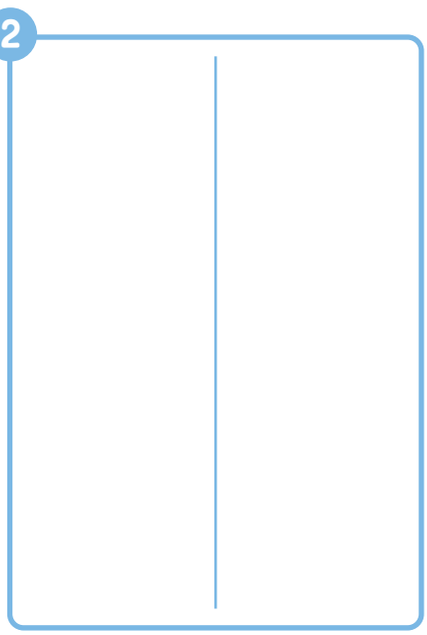

$4 + 4 = \square$

$$\begin{array}{r} \square \\ +\ \square \\ \hline \square \end{array}$$

3

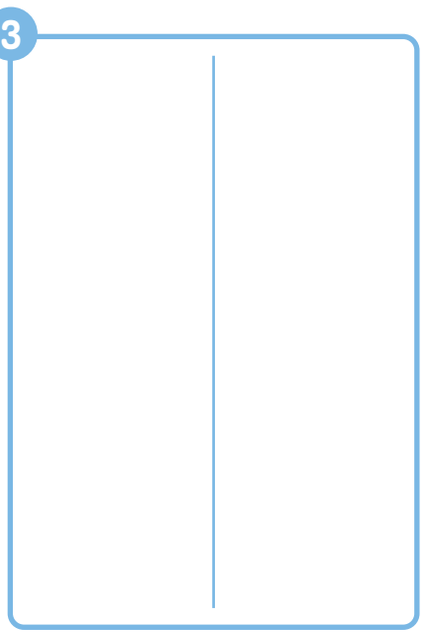

$2 + 6 = \square$

$$\begin{array}{r} \square \\ +\ \square \\ \hline \square \end{array}$$

4

3 + 5 = ☐

+ ☐
☐
―――――
☐

5

7 + 2 = ☐

+ ☐
☐
―――――
☐

6

1 + 8 = ☐

+ ☐
☐
―――――
☐

C 看图写出正确的算式

1

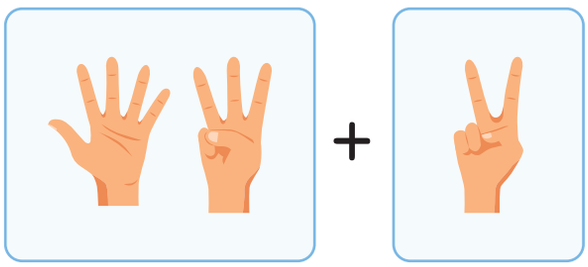

8 + 2 = ☐

2

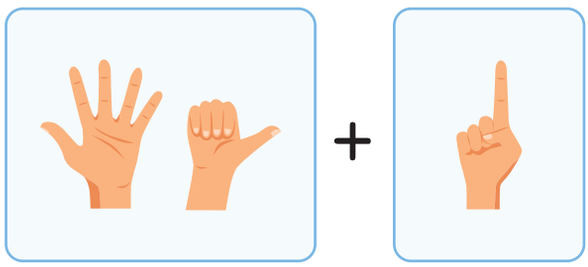

☐ + ☐ = ☐

3

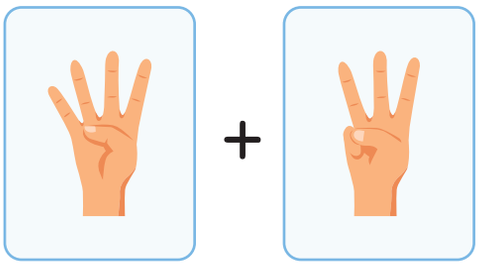

☐ + ☐ = ☐

4

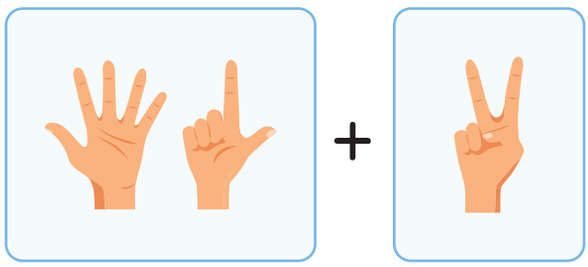

☐ + ☐ = ☐

5

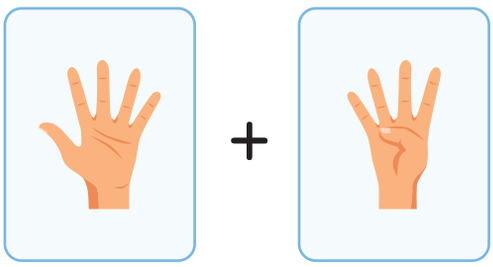

☐ + ☐ = ☐

6

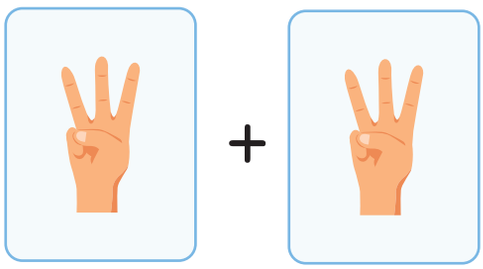

☐ + ☐ = ☐

D 算一算，把正确的答案填上

1) 4 + 4 =

2) 3 + 5 =

3) 3 + 1 =

4) 2 + 2 =

5) 2 + 5 =

6) 7 + 1 =

7) 3 + 6 =

8) 3 + 3 =

9) 2 + 1 =

10) 5 + 4 =

11) 4 + 2 =

12) 6 + 3 =

13) 7 + 2 =

14)

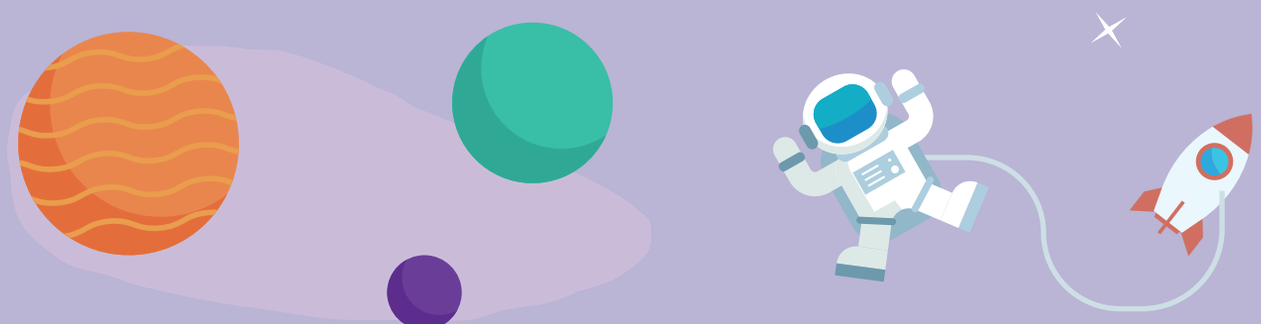

1 + 8 =

E 故事数学（一）

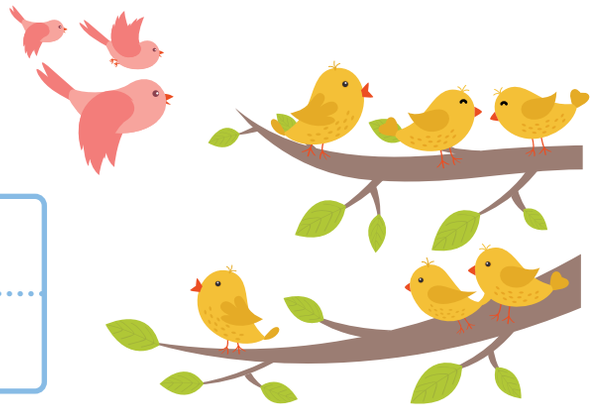

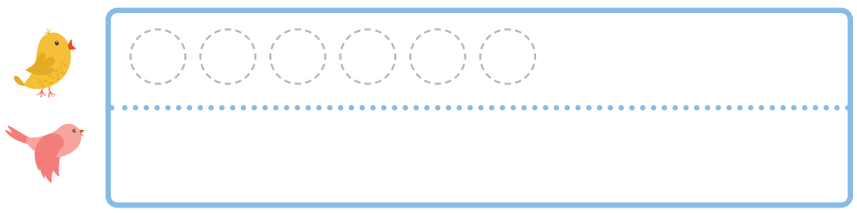

1 树上有6只小鸟，又飞来了3只。
共有几只小鸟在树上？

□ + □ = □

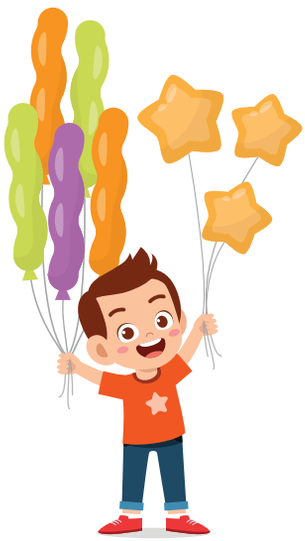

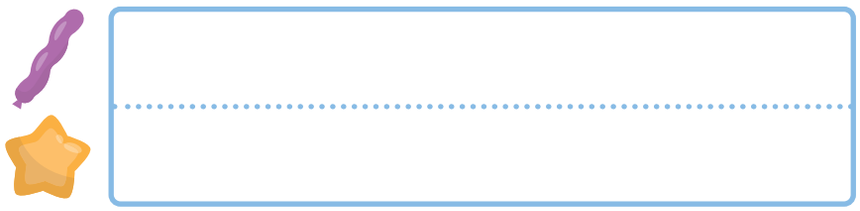

2 小乐有5个气球，又买了3个
小乐共有几个气球？

□ + □ = □

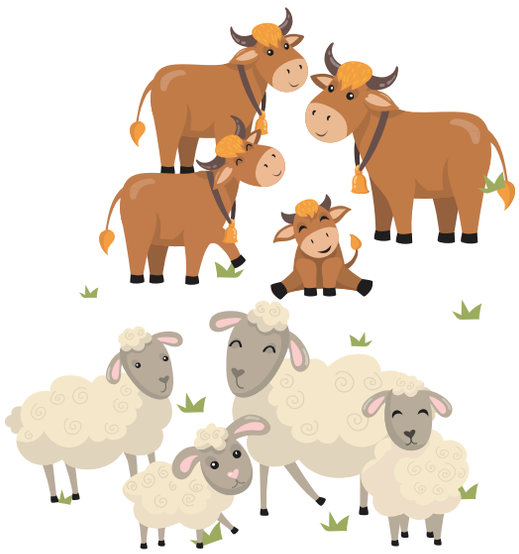

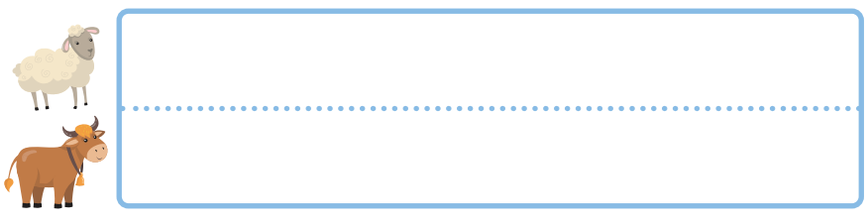

3 农场有4只羊和4只牛。
共有几只动物？

□ + □ = □