看图说故事（四）　　姓名：_____

先看图讲一讲数学故事，再列一列算式。

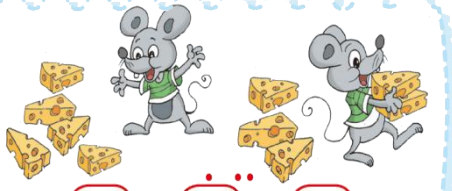

□－□＝□

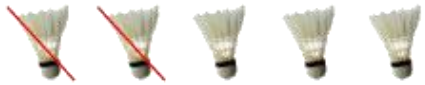

□－□＝□

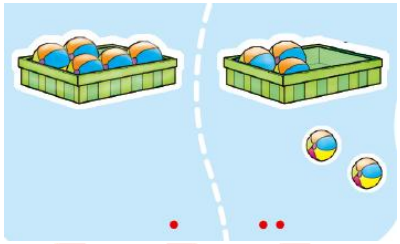

□－□＝□

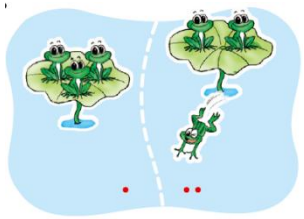

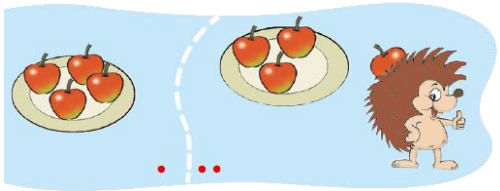

□－□＝□

还剩下多少？

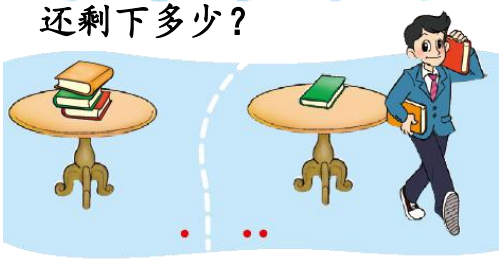

□－□＝□

还剩下多少？

□－□＝□

看图说故事（四）　　姓名：_____

先看图讲一讲数学故事，再列一列算式。

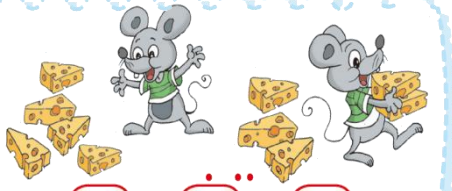

□－□＝□

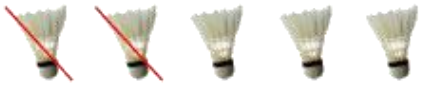

□－□＝□

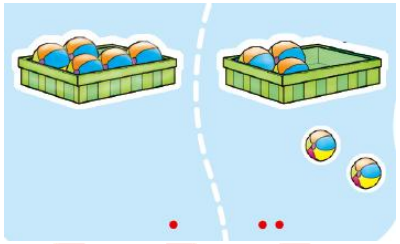

□－□＝□

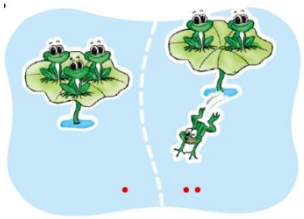

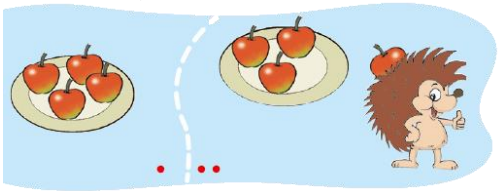

□－□＝□

还剩下多少？

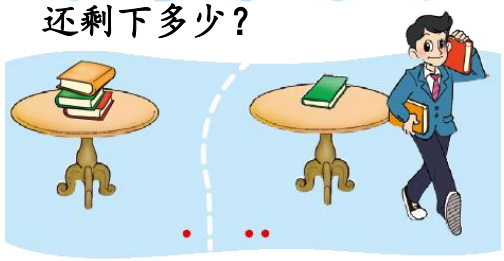

□－□＝□

还剩下多少？

□－□＝□