Deep Learning (Fall 2020)

Homework 2

Due: 23:59 Dec 2, 2020

- You are allowed to use high-level API, such as Keras, slim, TFLearn, etc.
- If you implement all computations by yourself, including backpropagation and optimization algorithm, you will get extra points (50% of the score you get, i.e., 1.5 times of your HW2 score).

1 Using Convolutional Neural Network for Image Recognition

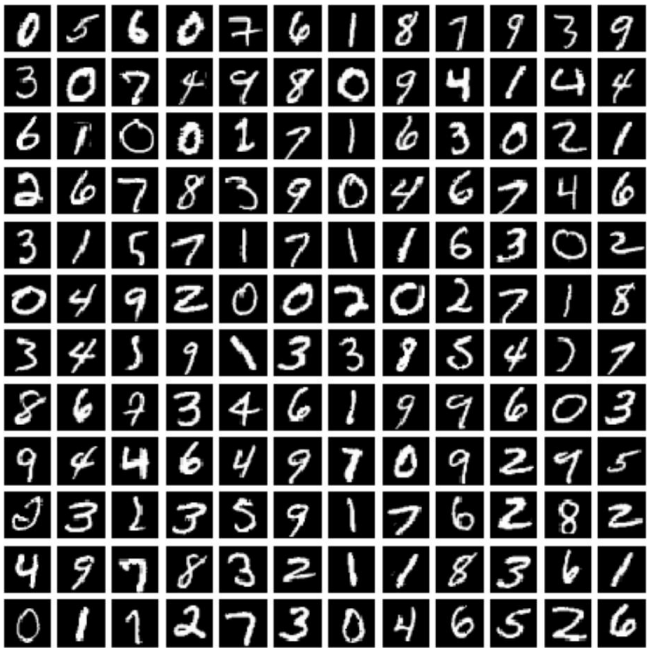

Figure 1: Examples of handwritten digits

In this exercise, you will construct a convolutional neural network (CNN) for image recognition using the MNIST dataset. This dataset is a subset of a larger set available from NIST. The MNIST dataset contains a total of 70, 000 images of handwritten digits from 0 to 9 with corresponding labels, of which 55, 000 examples are in the training set, 5, 000 in the validation set, and 10, 000 in the test set. The digits have been size-normalized and centered in a fixed- size image, so you don't need to do any preprocessing to the images. The picture below is an example of the MNIST data:

You can download the dataset from: http://yann.lecun.com/exdb/mnist/, or use the code below:

```
from tensorflow.examples. tutorials.mnist import input_data
minst = input_data.read_data_sets("MNIST_data/",one_hot=True)
training_data = mnist.train.images
training_label = mnist.train.labels
```

(Hint: 'train' can be replaced with 'test' or 'validation')

1-1

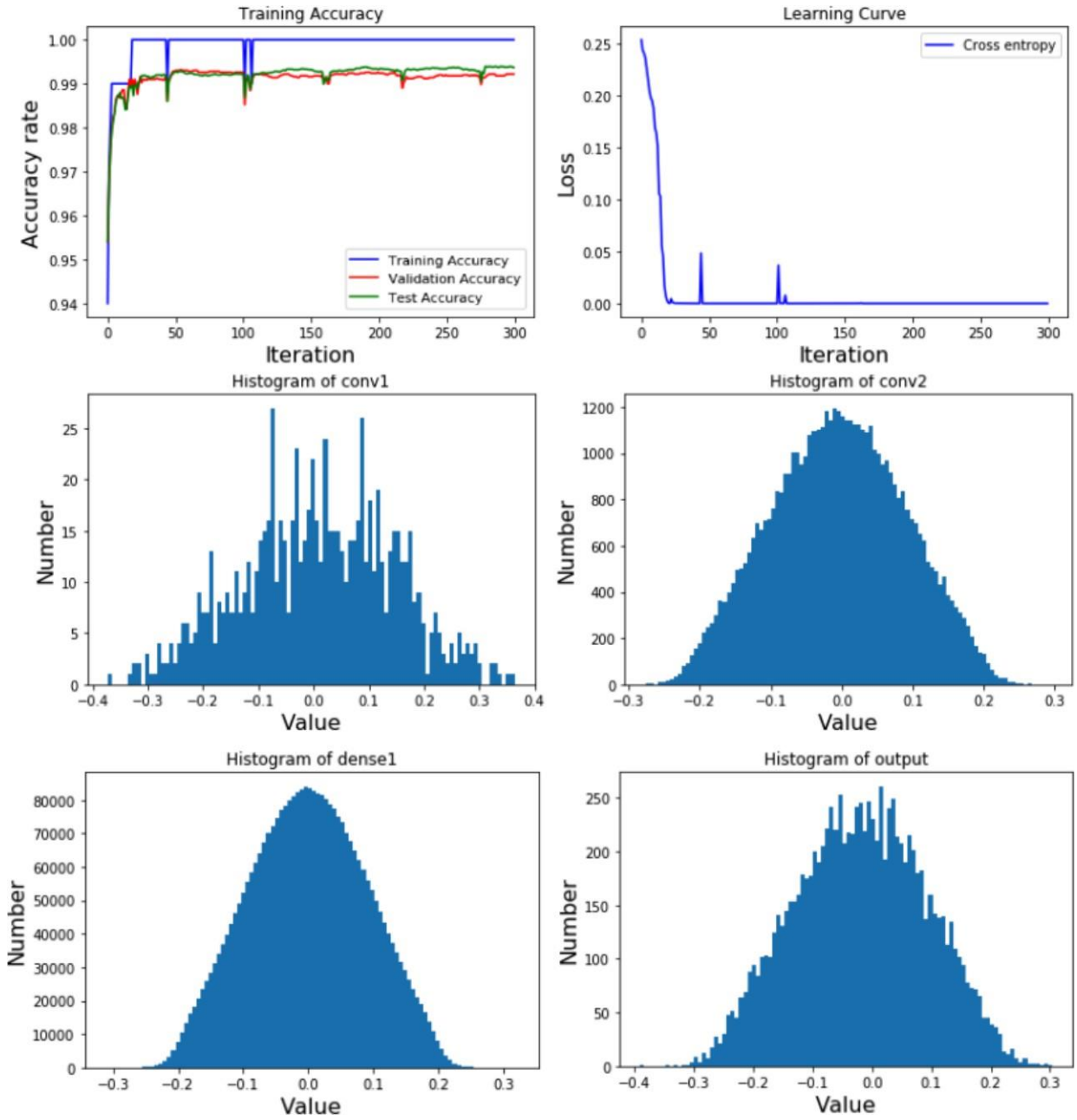

Figure 2: Training accuracy, learning curve, and histograms of layers

Please implement a CNN for image recognition using the MNIST dataset. You have to design your network architecture and analyze the effect of different stride size and filter size. Also, plot the learning curve, accuracy of training and test sets, and distributions of weights and biases.

1-2

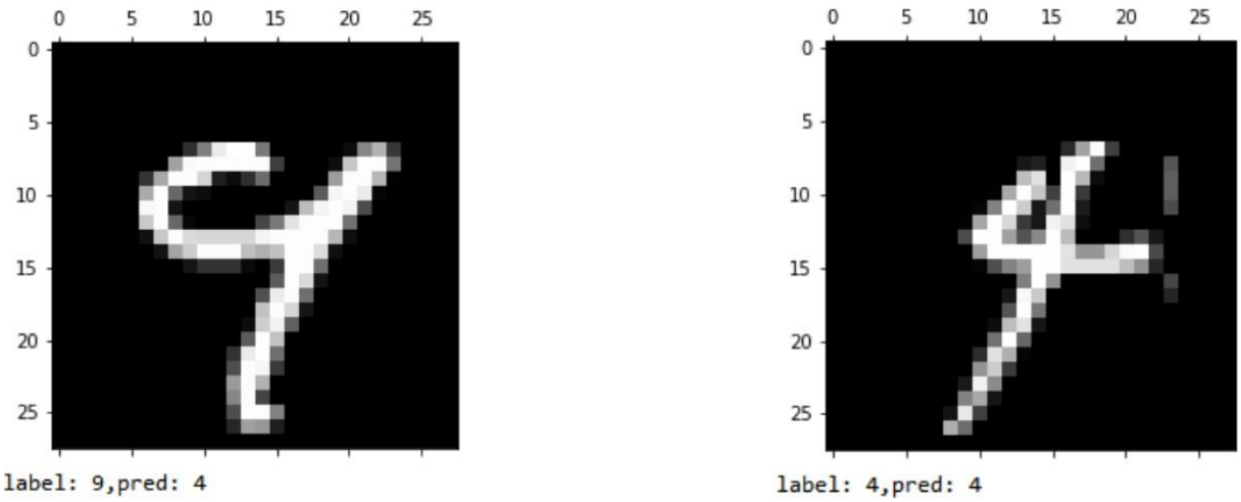

Figure 3: Examples of correctly classified and miss- images

Show some examples of correctly classified and miss-classified images and discuss your results.

1-3

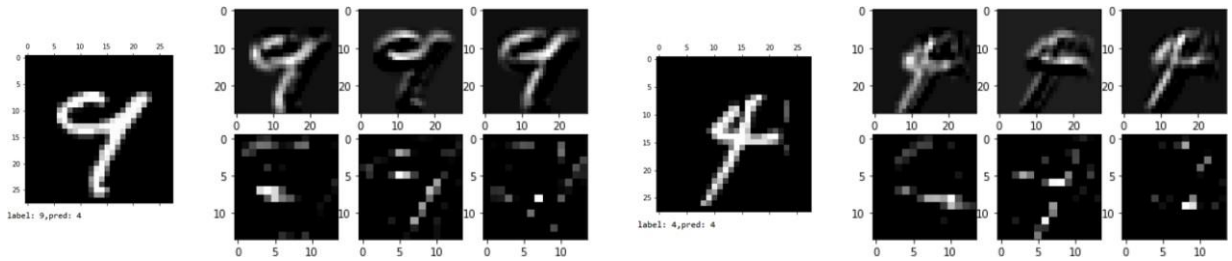

Figure 4: Examples of feature maps

Following 1-2, observe the feature maps from different convolutional layers and describe how a feature map changes with increasing depth.

1-4

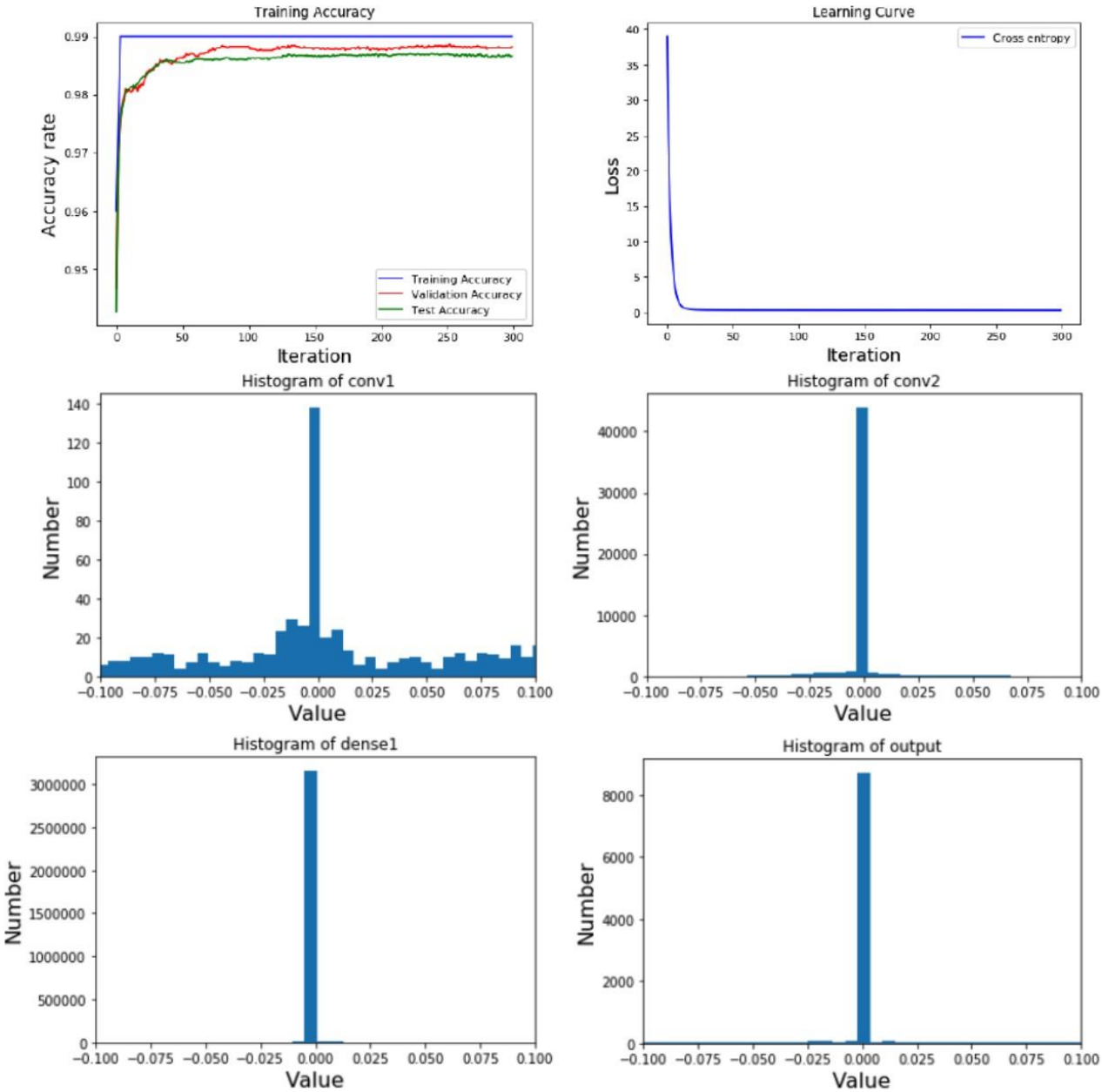

Figure 5: Results of a CNN with L2 regularization

Following 1-1, please add L2 regularization to the CNN implemented in 1-1 and discuss its effect.

$$E = -\frac{1}{N}\sum_{n=1}^{N}\sum_{k=1}^{K} y_{nk} \ln t_{nk} + \alpha ||w||_2^2$$

2 Preprocessing Before Using Convolutional Neural Network for Image Recognition

This exercise is similar to exercise 1 but using the CIFAR-10 dataset. Since this dataset hasn't been processed beforehand, you need to do the preprocessing yourself and describe the preprocessing in section 2-5 of your report. The rest is identical to exercise 1. The link where you can get the CIFAR-10 dataset is below and please refer to the website for more information about the dataset.
https://www.cs.toronto.edu/~kriz/cifar.html