Downloaded From: www.rrbexamportal.com

RAILWAY RECRUITMENT BOARDS
रेलवे भर्ती बोर्ड

RRB NTPC 6th April 2016 Shift 2

Roll No:	18344477260108
Participants Name:	VINOTH KUMAR
Test Center Name:	Periyar Maniammai University
Test Date:	06/04/2016
Test Time:	12:30 PM - 2:00 PM
Subject:	RRB NTPC Graduate

1. Options shown in green color with a tick icon are correct
2. Chosen option on top right of the question indicates the option selected by the candidate

Q.1 A recently discovered bird species named 'Himalayan Forest Thrush' was found in _____.

A. Dehradun
B. Northeast India
C. Uttarakhand
D. Ladakh Region

Question ID : **9888371368**
Status : **Answered**
Chosen Option : **3**

Ans
✗ 1. C
✓ 2. B
✗ 3. D
✗ 4. A

Q.2 Leprosy is also known as

A. Angina
B. Hansen's disease
C. Gaucher disease
D. Hodgkin disease

Question ID : **9888371371**
Status : **Not Attempted**
Chosen Option : **--**

Ans
✗ 1. C
✗ 2. A
✗ 3. D
✓ 4. B

Q.3 Find the odd one out in relation world heritage sites.

A. Rashtrapati Bhavan
B. Chatrapati Shivaji Terminus
C. Taj Mahal
D. Sun Temple

Question ID : **9888371359**
Status : **Answered**
Chosen Option : **2**

Ans
✓ 1. A
✗ 2. B
✗ 3. D
✗ 4. C

Q.4 One side of a rectangle is 12 m and its diagonal is 13 m. Find its area.

A. 60 sq.m
B. 55 sq.m
C. 50 sq.m
D. 45 sq.m

Question ID : **9888371402**
Status : **Answered**
Chosen Option : **2**

Downloaded From: www.rrbexamportal.com COURTESY:RRB

Downloaded From: www.rrbexamportal.com

Ans
✗ 1. D
✓ 2. A
✗ 3. B
✗ 4. C

Q.5 Who was the coach for U-19 World Cup (2016) held in Bangladesh?

Question ID : **9888371358**
Status : **Not Attempted**
Chosen Option : **--**

A. Rahul Dravid
B. Virendra Sehwag
C. Sourav Ganguly
D. Anil Kumble

Ans
✓ 1. A
✗ 2. D
✗ 3. C
✗ 4. B

Q.6 **Read the given statements carefully and answer the question.**

Statement:

I. Domestic price of petrol has gone down.
II. International price of crude oil has decreased.

Question ID : **9888371441**
Status : **Answered**
Chosen Option : **1**

A. I is the cause and II is the effect.
B. II is the cause and I is the effect.
C. I and II are independent of each other.
D. I and II are effects of independent causes.

Ans
✓ 1. B
✗ 2. C
✗ 3. D
✗ 4. A

Q.7 In a map drawn to a scale of 1 cm = 18.5 km, the distance between places A and B = 22.25 cm. Find the actual distance in kilometer.

Question ID : **9888371383**
Status : **Answered**
Chosen Option : **2**

A. 411.625
B. 425.615
C. 412.625
D. 405.615

Ans
✗ 1. C
✓ 2. A
✗ 3. B
✗ 4. D

Q.8 Find the odd one out.

Question ID : **9888371342**
Status : **Answered**
Chosen Option : **3**

A. Silent valley
B. Silicon valley
C. Indus valley
D. Damodar valley

Ans
✗ 1. C
✗ 2. A
✓ 3. B
✗ 4. D

Q.9 Who was conferred the Arjuna Award for badminton in 2015?

Question ID : **9888371352**
Status : **Answered**
Chosen Option : **1**

A. Kidambi Srikanth
B. Saina Nehwal
C. Chetan Anand
D. Rohit Sharma

Downloaded From: www.rrbexamportal.com COURTESY:RRB

Downloaded From: www.rrbexamportal.com

Ans
✗ 1. B
✗ 2. D
✗ 3. C
✓ 4. A

Q.10 If '**you are john**' is written as '**net let fat**', '**who are you**' is '**let wet net**' and '**john is good**' is '**get set fat**', which represents 'is'?

A. set
B. get
C. fat
D. cannot be determined.

Question ID : **9888371413**
Status : **Answered**
Chosen Option : **2**

Ans
✗ 1. C
✓ 2. D
✗ 3. B
✗ 4. A

Q.11 Till the end of 2015, India has established _____ research stations in Antarctica.

A. 2
B. 3
C. 4
D. 5

Question ID : **9888371376**
Status : **Answered**
Chosen Option : **1**

Ans
✗ 1. D
✓ 2. B
✗ 3. C
✗ 4. A

Q.12 A train running at 60 kmph crosses a pole in 30 seconds. What is the length of the train?

A. 250 m
B. 750 m
C. 500 m
D. 450 m

Question ID : **9888371393**
Status : **Answered**
Chosen Option : **3**

Ans
✗ 1. A
✗ 2. D
✓ 3. C
✗ 4. B

Q.13 Jantar Mantar in Delhi was built by Maharaja _____.

A. Jai Singh I of Jaipur
B. Jai Singh II of Jaipur
C. Ram Singh I
D. Bishan Singh

Question ID : **9888371360**
Status : **Not Attempted**
Chosen Option : **--**

Ans
✓ 1. B
✗ 2. D
✗ 3. A
✗ 4. C

Q.14 **A statement followed by some conclusions are given below.**

Statement: Customer service cannot be enforced. It has to come from within.

Conclusions:

I. Customer service should be voluntary.
II. Employees do not serve customers.

Find which of the given conclusions logically follow from the given statement.

A. Only conclusion I follows.
B. Only conclusion II follows.
C. Both I and II follow.
D. Neither I nor II follows.

Question ID : **9888371442**
Status : **Answered**
Chosen Option : **1**

Ans
✗ 1. D

Downloaded From: www.rrbexamportal.com COURTESY:RRB

Downloaded From: www.rrbexamportal.com

✗ 2. C

✓ 3. A

✗ 4. B

Q.15 As per the India State Forest Report 2015, _____ has the largest forest cover in terms of its area.

A. Assam
B. Jammu and Kashmir
C. Madhya Pradesh
D. Arunachal Pradesh

Question ID : **9888371354**
Status : **Answered**
Chosen Option : **2**

Ans
✗ 1. D
✓ 2. C
✗ 3. A
✗ 4. B

Q.16 **9876 + 34.567 - ? = 9908.221**

A. 23.45
B. 234.6
C. 2.345
D. 2.346

Question ID : **9888371385**
Status : **Answered**
Chosen Option : **4**

Ans
✗ 1. A
✗ 2. B
✗ 3. C
✓ 4. D

Q.17 A's share is 2 times that of B whose share is 3 times that of C. Rs. 1800/- is to be given to them in that ratio. B's share is

A. Rs. 1080
B. Rs. 540
C. Rs. 180
D. Rs. 900

Question ID : **9888371388**
Status : **Answered**
Chosen Option : **1**

Ans
✓ 1. B
✗ 2. C
✗ 3. D
✗ 4. A

Q.18 **Cell phone : Communication : : Cycle : ?**

A. Walking
B. Gym
C. Mechanization
D. Transportation

Question ID : **9888371418**
Status : **Answered**
Chosen Option : **1**

Ans
✓ 1. D
✗ 2. C
✗ 3. B
✗ 4. A

Q.19 Name the security force which does not fall under Union Home ministry.

A. Sashastra Seema Bal
B. Border Security Force
C. Railway Protection Force
D. Indo-Tibetan Border Police Force

Question ID : **9888371356**
Status : **Not Attempted**
Chosen Option : **--**

Ans
✗ 1. D
✗ 2. A
✓ 3. C
✗ 4. B

Q.20

Question ID : **9888371367**
Status : **Answered**
Chosen Option : **1**

Downloaded From: www.rrbexamportal.com COURTESY:RRB

Downloaded From: www.rrbexamportal.com

The greenhouse gas which is called laughing gas is

A. Methane
B. Carbon dioxide
C. Nitrous oxide
D. Sulphur dioxide

Ans
✔ 1. C
✘ 2. D
✘ 3. A
✘ 4. B

Q.21 If $(a + b + c) = 6$ and $a^2 + b^2 + c^2 = 14$, then $(ab + bc + ca) = ?$

Question ID : **9888371401**
Status : **Answered**
Chosen Option : **1**

A. 22
B. 11
C. 33
D. 44

Ans
✔ 1. B
✘ 2. D
✘ 3. A
✘ 4. C

Q.22 Which one is called the dwarf planet?

Question ID : **9888371377**
Status : **Answered**
Chosen Option : **3**

A. Venus
B. Mercury
C. Moon
D. Pluto

Ans
✘ 1. B
✘ 2. C
✔ 3. D
✘ 4. A

Q.23 Major part of biogas is _____.

Question ID : **9888371364**
Status : **Answered**
Chosen Option : **4**

A. Hydrogen
B. Nitrogen
C. Methane
D. Carbon dioxide

Ans
✘ 1. D
✘ 2. A
✘ 3. B
✔ 4. C

Q.24 Mac OS was introduced by

Question ID : **9888371379**
Status : **Answered**
Chosen Option : **1**

A. IBM
B. Microsoft
C. Apple
D. Micromax

Ans
✔ 1. C
✘ 2. B
✘ 3. A
✘ 4. D

Q.25

Question ID : **9888371414**

Downloaded From: www.rrbexamportal.com COURTESY:RRB

Downloaded From: www.rrbexamportal.com

Find the missing (?) in the series:

BDACE, GIFHJ, ? , QSPRT.....

A. LMKNO
B. NLKOM
C. LNKMO
D. KLNOM

Status : **Answered**
Chosen Option : **1**

Ans
✔ 1. C
✘ 2. A
✘ 3. D
✘ 4. B

Q.26 Find the least number required to be added to 3105 so that it is exactly divisible by 3, 4, 5 and 6.

A. 95
B. 120
C. 115
D. 105

Question ID : **9888371386**
Status : **Answered**
Chosen Option : **2**

Ans
1. D
2. C
3. A
4. B

Note: For this question, discrepancy is found in question/answer. So, This question is i gnored for all candidates.

Q.27 Two vessels of equal volume contain milk and water in the ratio 1:3 and 2:1. If they are mixed together, what is the new ratio?

A. 11:13
B. 13:11
C. 9:11
D. 11:9

Question ID : **9888371389**
Status : **Not Attempted**
Chosen Option : **--**

Ans
✔ 1. A
✘ 2. B
✘ 3. D
✘ 4. C

Q.28 _____ extinguishes fire.

A. O_2
B. CO_2
C. SO_2
D. NO_2

Question ID : **9888371363**
Status : **Answered**
Chosen Option : **2**

Ans
✘ 1. D
✔ 2. B
✘ 3. C
✘ 4. A

Q.29 Four pairs of words are given. Find the odd one out.

A. Saturn : Planet
B. Sun : Star
C. Milky Way : Constellation
D. Titan : Satellite

Question ID : **9888371421**
Status : **Answered**
Chosen Option : **1**

Ans
✔ 1. C
✘ 2. D
✘ 3. B
✘ 4. A

Q.30

Question ID : **9888371343**
Status : **Not Attempted**
Chosen Option : **--**

Downloaded From: www.rrbexamportal.com COURTESY:RRB

Downloaded From: www.rrbexamportal.com

RRB NTPC

Railway Recruitment Board

RRB NTPC (Tier -1 & Tier -2) Exam

- RRB NTPC (Tier -1) Exam
- RRB NTPC (Tier -2) Exam
- Exam PAPERS
- Exam Syllabus
- Eligibility
- Medical Fitness
- RRB Post Preference & Zones List
- परीक्षा सिलेबस "Exam Syllabus in Hindi"
- Printed Study Material (English Medium)
- RRB NTPC Exam for Aptitude Test
- RRB NTPC Exam for Typing Skill Test

CLICK HERE

Disclaimer: rrbexamportal.com is not at associated with Railway Recruitment Board,
For RRB official website visit - www.rrcb.gov.in

Downloaded From: www.rrbexamportal.com COURTESY:RRB

Downloaded From: www.rrbexamportal.com

After entering Bangladesh, the main branch of the Ganges is known as

A. Hooghly river
B. Jamuna river
C. Meghna river
D. Padma river

Ans
✗ 1. B
✗ 2. C
✓ 3. D
✗ 4. A

Q.31 The efficiency of work of P and Q are in the ratio 5 : 7. What will be the ratio of number of days taken by them to finish the work?

A. 7 : 5
B. 3 : 4
C. 4 : 3
D. 5 : 7

Question ID : **9888371390**
Status : **Answered**
Chosen Option : **1**

Ans
✓ 1. A
✗ 2. D
✗ 3. B
✗ 4. C

Comprehension:

Consider the following information and answer questions based on it.

Among 60 students, 12 like only algebra, 13 like only geometry, 10 like only trigonometry, 5 like both algebra and trigonometry, 8 like only physics, 5 like both physics and geometry and the remaining like both algebra and physics.

SubQuestion No : 32

Q.32 The number of students who like physics but not geometry is

A. 8
B. 13
C. 15
D. 17

Question ID : **9888371435**
Status : **Answered**
Chosen Option : **2**

Ans
✓ 1. C
✗ 2. A
✗ 3. B
✗ 4. D

Comprehension:

Consider the following information and answer questions based on it.

Among 60 students, 12 like only algebra, 13 like only geometry, 10 like only trigonometry, 5 like both algebra and trigonometry, 8 like only physics, 5 like both physics and geometry and the remaining like both algebra and physics.

SubQuestion No : 33

Q.33 How many students like more than one subject?

A. 5
B. 10
C. 12
D. 17

Question ID : **9888371434**
Status : **Answered**
Chosen Option : **3**

Ans
✗ 1. A
✗ 2. B
✓ 3. D
✗ 4. C

Comprehension:

Consider the following information and answer questions based on it.

Among 60 students, 12 like only algebra, 13 like only geometry, 10 like only trigonometry, 5 like both algebra and trigonometry, 8 like only physics, 5 like both physics and geometry and the remaining like both algebra and physics.

Downloaded From: www.rrbexamportal.com COURTESY:RRB

Downloaded From: www.rrbexamportal.com

SubQuestion No : 34

Q.34 The ratio of students who like algebra to those who like geometry is

A. 12 : 13
B. 4 : 3
C. 17 : 18
D. 17 : 13

Question ID : **9888371433**
Status : **Not Attempted**
Chosen Option : **--**

Ans
✗ 1. C
✗ 2. D
✗ 3. A
✓ 4. B

Q.35 Sagar has two daughters, Lata and Asha. Asha's only paternal aunt's son's grandfather is Aniket. How is Sagar related to Aniket's wife?

A. Father
B. Son
C. Grandson
D. Grandfather

Question ID : **9888371423**
Status : **Answered**
Chosen Option : **2**

Ans
✗ 1. C
✓ 2. B
✗ 3. D
✗ 4. A

Q.36 If **OWL = 50** and **N = 14**, then **TIME** is

A. 45
B. 47
C. 43
D. 49

Question ID : **9888371410**
Status : **Answered**
Chosen Option : **3**

Ans
✗ 1. D
✗ 2. C
✓ 3. B
✗ 4. A

Q.37 In a certain code, '**ride**' = **3218**, '**talk**' = **7564**, '**dirt**' = **4213** and '**like**' = **8562**. Which digit represents 'a'?

A. 9
B. 3
C. 5
D. 7

Question ID : **9888371411**
Status : **Answered**
Chosen Option : **4**

Ans
✗ 1. A
✗ 2. B
✗ 3. C
✓ 4. D

Q.38 Which of the following is not true in relation to the Global Positioning System?

A. It is a space-based navigation system.
B. It can predict cyclones.
C. It can be used to map vehicular traffic.
D. It can be used for in-car navigation

Question ID : **9888371378**
Status : **Answered**
Chosen Option : **3**

Ans
✗ 1. A
✗ 2. D
✓ 3. B
✗ 4. C

Q.39 If the posts of the President and Vice-president fall vacant, who will act as the President of India?

A. Speaker of Lok Sabha
B. Prime Minister of India
C. Chief Justice of India
D. Union Council of Ministers

Question ID : **9888371355**
Status : **Answered**
Chosen Option : **2**

Ans
✗ 1. B
✓ 2. C

Downloaded From: www.rrbexamportal.com COURTESY:RRB

Downloaded From: www.rrbexamportal.com

✗ 3. A

✗ 4. D

Q.40 The average of first three out of four numbers is 18. The average of last three numbers is 14. The sum of first and last number is 16. The last number is

A. 17
B. 13
C. 9
D. 7

Question ID : **9888371408**
Status : **Not Attempted**
Chosen Option : **--**

Ans 1. C
2. D
3. A
4. B

Note: For this question, discrepancy is found in question/answer. So, This question is i gnored for all candidates.

Q.41 The difference between the ages of two sisters is 2 years when father's age was 52. Father is elder by 2 years to mother. Elder sister's age is half of mother's age. Find the age of younger sister.

A. 27
B. 21
C. 25
D. 23

Question ID : **9888371380**
Status : **Not Attempted**
Chosen Option : **--**

Ans
✗ 1. C
✓ 2. D
✗ 3. B
✗ 4. A

Q.42 The maturity value after three years, of a certain sum at 15% p.a. simple interest, is Rs. 8,700/-. Find the principal amount.

A. Rs. 5,000
B. Rs. 6,000
C. Rs. 5,500
D. Rs. 6,500

Question ID : **9888371395**
Status : **Answered**
Chosen Option : **1**

Ans
✓ 1. B
✗ 2. C
✗ 3. A
✗ 4. D

Q.43 If **PIXIE** is **OHXHD** then **ELEANOR** is

A. DKDAMNQ
B. DDKAMNR
C. DKDANMR
D. DJDAMNQ

Question ID : **9888371412**
Status : **Answered**
Chosen Option : **4**

Ans
✗ 1. B
✗ 2. D
✗ 3. C
✓ 4. A

Q.44 The marked prices of big and small note books are Rs. 10 and Rs. 15 respectively. A student bought 5 dozen small and 10 dozen big note books at a total discount of 5%. Find the total discount amount.

A. Rs. 100
B. Rs. 110
C. Rs. 120
D. Rs. 130

Question ID : **9888371396**
Status : **Answered**
Chosen Option : **1**

Ans 1. C
2. D
3. A
4. B

Note: For this question, discrepancy is found in question/answer. So, This question is i gnored for all candidates.

Q.45 An event happening once in 4 years is described as

A. Biennial
B. Quadrennial
C. Triennial
D. Perennial

Question ID : **9888371341**
Status : **Answered**
Chosen Option : **1**

Ans ✓ 1. B

Downloaded From: www.rrbexamportal.com COURTESY:RRB

Downloaded From: www.rrbexamportal.com

✗ 2. D

✗ 3. A

✗ 4. C

Q.46 Read the following data carefully and answer the question based on it.

Question ID : **9888371422**
Status : **Answered**
Chosen Option : **3**

(i) 'A + G' means 'A is mother of G'
(ii) 'A ÷ G' means 'A is daughter of G'
(iii) 'A – G' means 'A is husband of G'
(iv) 'A × G' means 'A is maternal aunt of G'

If L + M × N then how is L related to N?

A. Aunt
B. Mother
C. Daughter
D. Grandmother

Ans
✗ 1. B
✗ 2. C
✓ 3. D
✗ 4. A

Q.47 Find the value of $[(525+252)^2 - (525-252)^2] / (525 \times 252)$.

Question ID : **9888371384**
Status : **Answered**
Chosen Option : **3**

A. 3
B. 4
C. 5
D. 6

Ans
✗ 1. C
✗ 2. A
✓ 3. B
✗ 4. D

Q.48 If $2\cos\theta = \sqrt{3}$, $\cos\theta \times \tan\theta$ =?

Question ID : **9888371406**
Status : **Not Attempted**
Chosen Option : **--**

A. 1
B. $\sqrt{3}/3$
C. $\sqrt{3}/2$
D. 1/2

Ans
✗ 1. A
✓ 2. D
✗ 3. B
✗ 4. C

Q.49 A generator converts

Question ID : **9888371362**
Status : **Answered**
Chosen Option : **3**

A. mechanical energy into electrical energy.
B. electrical energy into chemical energy.
C. thermal energy into electrical energy.
D. electrical energy into light energy.

Ans
✗ 1. B
✗ 2. C
✓ 3. A
✗ 4. D

Q.50 A man has equal number of five, ten and twenty rupee notes amounting to Rs. 385. Find the total number of notes?

Question ID : **9888371381**
Status : **Answered**
Chosen Option : **2**

A. 13
B. 11
C. 15
D. 21

Ans 1. C

Downloaded From: www.rrbexamportal.com COURTESY:RRB

Downloaded From: www.rrbexamportal.com

2. B
3. D
4. A

Note: For this question, discrepancy is found in question/answer. So, This question is i gnored for all candidates.

Q.51 Which key combination is used for pasting text in MS Word?

A. Ctrl + v
B. Ctrl + z
C. Alt + r
D. Alt + F4

Question ID : **9888371373**
Status : **Answered**
Chosen Option : **1**

Ans
✔ 1. A
✘ 2. C
✘ 3. B
✘ 4. D

Q.52 Find the median of the data set: **1.9, 8.4, 3.6, 5.8**

A. 5.1
B. 4.8
C. 5.2
D. 5.6

Question ID : **9888371407**
Status : **Not Attempted**
Chosen Option : **--**

Ans
1. C
2. A
3. B
4. D

Note: For this question, discrepancy is found in question/answer. So, This question is i gnored for all candidates.

Q.53 In the following equation, if the mathematical operators '–' and '×' are interchanged then the value of $4 - 6 + 1 \times 15 \div 3$ will be

A. 24
B. 20
C. –5
D. –4

Question ID : **9888371417**
Status : **Answered**
Chosen Option : **2**

Ans
✘ 1. D
✔ 2. B
✘ 3. C
✘ 4. A

Q.54 Which one is not a network protocol?

A. SSH
B. HTML
C. PPP
D. POP

Question ID : **9888371372**
Status : **Not Attempted**
Chosen Option : **--**

Ans
✔ 1. B
✘ 2. C
✘ 3. A
✘ 4. D

Q.55 The mean of first 11 natural numbers is

A. 5.5
B. 6
C. 6.6
D. 5

Question ID : **9888371409**
Status : **Answered**
Chosen Option : **1**

Ans
✔ 1. B
✘ 2. C
✘ 3. D
✘ 4. A

Downloaded From: www.rrbexamportal.com COURTESY:RRB

Downloaded From: www.rrbexamportal.com

RRB NTPC EXAM Study Kit

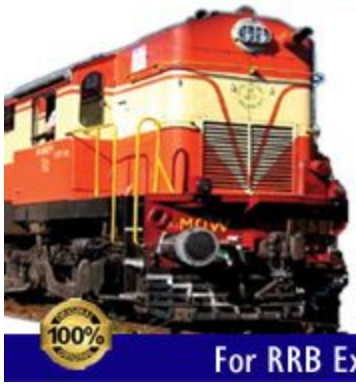

- 100% Exam Syllabus Covered
- 4 Books, 950+ Pages
- Mathematics, General Intelligence & Reasoning,
- General Science, General Awareness
- Previous year Solved Papers
- Mock Tests with Answers
- 1 Year Current Affairs

SPECIAL OFFER

~~₹ 6,000/-~~

₹1,999/- Only

For RRB Exam Courses & Study Materials Call Us at: +91-8800734161

What you will get:

- 100% Syllabus Covered in printed format.
- 4 Booklets
  - General Intelligence & Reasoning
  - General Awareness
  - Arithmetic
  - General Science
- 950+ Pages
- One Year Current Affairs (PDF Copy)
- Guidance & Support from Our Experts

Price of the Kit:

~~Rs. 6,000~~

Rs. 1,999/-

(Limited time Offer)

Buy Online

VISA Maestro MasterCard RuPay

Net Banking

Order Online (100% Safe)

अन्य भुगतान विकल्प (Offline Payment Options)

50% OFF

CLICK HERE

Disclaimer: rrbexamportal.com is not at associated with Railway Recruitment Board,
For RRB official website visit - www.rrcb.gov.in

Downloaded From: www.rrbexamportal.com COURTESY:RRB

Downloaded From: www.rrbexamportal.com

Q.56 National Air Quality Index is determined on the basis of concentration of ____ pollutants.

A. 5
B. 6
C. 7
D. 8

Question ID : **9888371353**
Status : **Not Attempted**
Chosen Option : **--**

Ans
✗ 1. A
✓ 2. D
✗ 3. B
✗ 4. C

Q.57 Starting from her house a woman walks 15 km towards South. She turns right and walks 35 km. Again she turns right and walks 15 km. Then she turns left and walks 5 km. How far is her house now?

A. 35
B. 40
C. 50
D. 15

Question ID : **9888371382**
Status : **Answered**
Chosen Option : **1**

Ans
✓ 1. B
✗ 2. D
✗ 3. A
✗ 4. C

Q.58 Motion of a spinning 'top' is an example of

A. Centripetal Force
B. Centrifugal Force
C. Gravitational Force
D. Frictional Force

Question ID : **9888371361**
Status : **Answered**
Chosen Option : **3**

Ans
✗ 1. C
✗ 2. B
✓ 3. A
✗ 4. D

Q.59 **Read the given statements carefully and answer the question.**

Statements:

1. All teachers get angry.
2. Some teachers are sad.
3. Sad people may cry.

Which of the following conclusion is true?

A. All sad people cry.
B. Some teachers may cry.
C. All angry people are teachers.
D. All sad people get angry.

Question ID : **9888371440**
Status : **Answered**
Chosen Option : **3**

Ans
✗ 1. C
✗ 2. A
✓ 3. B
✗ 4. D

Q.60 If the mathematical operator '×' means A, '+' means R, '÷' means E and '–' means B, then the value of **24 B 6 E 2 A 9 R 17** is

A. 14
B. –3
C. 17
D. –10

Question ID : **9888371416**
Status : **Not Attempted**
Chosen Option : **--**

Ans
✗ 1. D
✓ 2. A
✗ 3. C
✗ 4. B

Downloaded From: www.rrbexamportal.com COURTESY:RRB

Downloaded From: www.rrbexamportal.com

Q.61 Which one is anti-virus?

A. CodeRed
B. Melissa
C. CryptoLocker
D. Dr.Web

Question ID : **9888371374**
Status : **Answered**
Chosen Option : **1**

Ans
✔ 1. D
✘ 2. C
✘ 3. A
✘ 4. B

Q.62 PM inaugurated the XII South Asian Games on 5th February 2016 at

A. Lucknow
B. Guwahati
C. Kolkata
D. Ahmadabad

Question ID : **9888371350**
Status : **Not Attempted**
Chosen Option : **--**

Ans
✘ 1. C
✘ 2. A
✘ 3. D
✔ 4. B

Q.63 Name the chess champion against whom Viswananthan Anand lost in 2014 World Chess Championship.

A. Vladimir Kramnik
B. Veselin Topalov
C. Boris Gelfand
D. Magnus Carlsen

Question ID : **9888371351**
Status : **Not Attempted**
Chosen Option : **--**

Ans
✘ 1. A
✔ 2. D
✘ 3. C
✘ 4. B

Q.64 Which one is different from the other three?

A. Spinach
B. Lentil
C. Coriander
D. Lettuce

Question ID : **9888371420**
Status : **Not Attempted**
Chosen Option : **--**

Ans
✔ 1. B
✘ 2. A
✘ 3. C
✘ 4. D

Q.65 Expand $(a - 4)^3$

A. $a^3 - 12a^2 + 48a + 64$
B. $a^3 - 48a^2 + 12a - 64$
C. $a^3 + 12a^2 - 48a - 64$
D. $a^3 - 12a^2 + 48a - 64$

Question ID : **9888371400**
Status : **Answered**
Chosen Option : **2**

Ans
✘ 1. C
✘ 2. A
✔ 3. D
✘ 4. B

Q.66 B does 50% of a work in 20 days. C joins B and they together finish the remaining work in 4 days. C alone can do the whole work in ___ days.

A. 10
B. 8
C. 12
D. 9

Question ID : **9888371391**
Status : **Answered**
Chosen Option : **1**

Downloaded From: www.rrbexamportal.com COURTESY:RRB

Downloaded From: www.rrbexamportal.com

Ans
✔ 1. A
✘ 2. C
✘ 3. D
✘ 4. B

Q.67 Losoong festival is popular in

Question ID : **9888371346**
Status : **Not Attempted**
Chosen Option : **--**

A. Himachal Pradesh
B. Sikkim
C. Arunachal Pradesh
D. Tripura

Ans
✘ 1. A
✘ 2. D
✘ 3. C
✔ 4. B

Q.68 The most popular folk dance of Tamil Nadu

Question ID : **9888371347**
Status : **Answered**
Chosen Option : **3**

A. Karagam
B. Koodiyattam
C. Yakshagana
D. Kathakali

Ans
✘ 1. B
✘ 2. C
✔ 3. A
✘ 4. D

Q.69 The loss in selling an article for Rs. 1235 was 5%. At what price should it be sold to get a profit of 10%?

Question ID : **9888371398**
Status : **Not Attempted**
Chosen Option : **--**

A. Rs. 1,335
B. Rs. 1,380
C. Rs. 1,430
D. Rs. 1,300

Ans
✘ 1. A
✘ 2. D
✘ 3. B
✔ 4. C

Q.70 If $22x - 40 = 207 + 3x$, then $x = ?$

Question ID : **9888371399**
Status : **Answered**
Chosen Option : **1**

A. 14
B. 13
C. 12
D. 11

Ans
✔ 1. B
✘ 2. C
✘ 3. D
✘ 4. A

Q.71 The ratio of two numbers is 4 : 3 and their HCF is 8. Find their LCM.

Question ID : **9888371387**
Status : **Not Attempted**
Chosen Option : **--**

A. 48
B. 96
C. 64
D. 84

Ans
✘ 1. C
✔ 2. B
✘ 3. A

Downloaded From: www.rrbexamportal.com COURTESY:RRB

Downloaded From: www.rrbexamportal.com

✗ 4. D

Q.72 The technique used for printing 'RESERVE BANK OF INDIA' appearing on the face of the Indian currency notes is

A. Intaglio printing
B. Micro lettering
C. Latent printing
D. Screen printing

Question ID : **9888371340**
Status : **Answered**
Chosen Option : **4**

Ans
✗ 1. D
✗ 2. C
✗ 3. B
✓ 4. A

Q.73 The aim of the Civil Disobedience Movement of 1929 was

A. complete disobedience of the orders of the British Government.
B. to protest the Chauri Chaura incident.
C. partial disobedience of the orders of the British Government.
D. to ensure all civil rights of the citizens are granted by the Government.

Question ID : **9888371349**
Status : **Answered**
Chosen Option : **1**

Ans
✓ 1. A
✗ 2. D
✗ 3. B
✗ 4. C

Q.74 The British Government agreed to grant independence to India in

A. 1944
B. 1945
C. 1946
D. 1947

Question ID : **9888371348**
Status : **Answered**
Chosen Option : **4**

Ans
✗ 1. B
✗ 2. A
✓ 3. C
✗ 4. D

Q.75 Y is R's mother's mother-in-law's only daughter and Q's wife. How is Q related to R?

A. Paternal Uncle
B. Nephew
C. Husband
D. Father

Question ID : **9888371424**
Status : **Answered**
Chosen Option : **3**

Ans
✗ 1. B
✗ 2. C
✓ 3. A
✗ 4. D

Q.76 Find the similarity in the following:

Ginger, Turnip, Carrot, Radish

A. All are red in colour.
B. All are round in shape.
C. All of them grow above the soil.
D. All are roots.

Question ID : **9888371419**
Status : **Answered**
Chosen Option : **1**

Ans
✓ 1. D
✗ 2. C
✗ 3. B
✗ 4. A

Q.77 Rearrange the jumbled letters to make a meaningful word and then select the one which is different.

A. SUVNE
B. APTLE
C. ARMS
D. RUJTIPE

Question ID : **9888371431**
Status : **Answered**
Chosen Option : **4**

Downloaded From: www.rrbexamportal.com COURTESY:RRB

Downloaded From: www.rrbexamportal.com

Ans
✗ 1. A
✗ 2. D
✗ 3. C
✓ 4. B

Q.78 The surface-to-air, Akash missile, was test fired from

Question ID : **9888371375**
Status : **Answered**
Chosen Option : **2**

A. Sriharikota
B. Abdul Kalam Island
C. Thumba
D. Pokhran

Ans
✗ 1. D
✓ 2. B
✗ 3. C
✗ 4. A

Q.79 An article was sold at Rs. 920 at a profit of 15%. Find the selling price to get a profit of 20%.

Question ID : **9888371397**
Status : **Answered**
Chosen Option : **2**

A. Rs. 1,000
B. Rs. 980
C. Rs. 960
D. Rs. 940

Ans
✗ 1. D
✓ 2. C
✗ 3. A
✗ 4. B

Q.80 Yeast used in making bread

Question ID : **9888371365**
Status : **Answered**
Chosen Option : **3**

A. acts as a catalyst for fermentation.
B. does not help the process of fermentation.
C. makes it tasty.
D. acts as a preservative.

Ans
✗ 1. D
✗ 2. B
✓ 3. A
✗ 4. C

Q.81 The area of a triangle is 456 sq.cm and its height is 24 cm. The length of its base is

Question ID : **9888371404**
Status : **Answered**
Chosen Option : **1**

A. 32
B. 36
C. 34
D. 38

Ans
✓ 1. D
✗ 2. B
✗ 3. A
✗ 4. C

Q.82 Louis Pasteur was known for discovery of

Question ID : **9888371370**
Status : **Answered**
Chosen Option : **4**

A. Polio vaccine
B. Chicken pox vaccine
C. Small pox vaccine
D. Rabies vaccine

Ans
✗ 1. B
✓ 2. D
✗ 3. A
✗ 4. C

Downloaded From: www.rrbexamportal.com COURTESY:RRB

Downloaded From: www.rrbexamportal.com

Q.83 Find the missing (?) in the series:

1, 1, 8, 4, 27, 9, ?, 16.....

Question ID : **9888371415**
Status : **Answered**
Chosen Option : **1**

A. 32
B. 48
C. 64
D. 72

Ans
✔ 1. C
✘ 2. D
✘ 3. A
✘ 4. B

Comprehension:

Consider the following information and answer questions based on it.

Seven students J, K, L, M, N, O and P are standing in a row, in random order, from left to right, such that –

1. P, O, K and N do not stand on any of the extreme ends.
2. J is to the immediate left of P and immediate right of O.
3. M is not at the center.
4. K is to the immediate right of N and immediate left of L.

SubQuestion No : 84

Q.84 The student standing to the immediate left of O is

Question ID : **9888371427**
Status : **Answered**
Chosen Option : **3**

A. L
B. J
C. M
D. P

Ans
✘ 1. B
✘ 2. A
✔ 3. C
✘ 4. D

Comprehension:

Consider the following information and answer questions based on it.

Seven students J, K, L, M, N, O and P are standing in a row, in random order, from left to right, such that –

1. P, O, K and N do not stand on any of the extreme ends.
2. J is to the immediate left of P and immediate right of O.
3. M is not at the center.
4. K is to the immediate right of N and immediate left of L.

SubQuestion No : 85

Q.85 Who is at the center of the row?

Question ID : **9888371426**
Status : **Answered**
Chosen Option : **2**

A. N
B. J
C. P
D. K

Ans
✘ 1. B
✔ 2. C
✘ 3. A
✘ 4. D

Comprehension:

Downloaded From: www.rrbexamportal.com COURTESY:RRB

Downloaded From: www.rrbexamportal.com

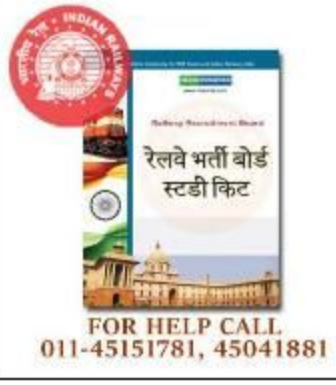

रेलवे भर्ती बोर्ड (आरआरबी)
परीक्षा अध्ययन सामग्री

- 100% Syllabus Covered
- 4 Comprehensive Books
- 1000 Pages
- Current Affairs (PDF)
- Practice MCQs
- Support and Guidance

Only
~~₹6,000/-~~
₹1,995/-
70% Off

RRB PORTAL
www.rrbportal.com

प्रिय अभ्यर्थियों,

आज इस गलाकाट प्रतिस्पर्धा के दौर में,हर जगह,हर क्षेत्र में मारामारी है। बात अगर सरकारी नौकरी की हो तो प्रतिस्पर्धा और भी कड़ी हो जाती है। जैसा की आप सभी जानते हैं RRBPORTAL विगत वर्षों से आप सबों को अंग्रेजी माध्यम में एक समग्र पाठ्यक्रम एवं मार्गदर्शन उपलब्ध करा रहा है। हमारे अध्ययन सामग्री की सफलता की दर करीब 70% है। विगत कुछ वर्षों की सरकारी विज्ञप्तियों (VACANCIES) पर नजर डालें तो आप देखेंगे की सर्वाधिक संख्या Railway के विज्ञप्तियों की है, और उसी अनुपात में भीड़ भी।

मित्रों इस परीक्षा में अंग्रेजी एवं हिंदी माध्यम के छात्र लगभग समान संख्या में सम्मिलित होते हैं,लेकिन हिंदी माध्यम से तैयारी करने वाले छात्रों के साथ सबसे बड़ी समस्या विश्वसनीय अध्ययन सामग्री एवं सही मार्गदर्शन की है।

आपकी इन्हीं समस्याओं और मांग को विचार में रखकर हमने नववर्ष में आपको हिंदी माध्यम में रेलवे भर्ती बोर्ड (आरआरबी), अध्ययन सामग्री उपलब्ध कराने का निर्णय लिया है। मित्रों हमने इस बात का पूरा ध्यान रखा है की आपको पाठ्यक्रम के अनुसार सारी चीजें एक जगह मिलें | हमने व्यवस्थित तरीके से लगभग 800पृष्टों में इस अध्ययन सामग्री को परीक्षोपयोगी बनाया है |

आप क्या प्राप्त करेंगे?

- **माध्यमः हिन्दी**
- **100 प्रतिशत पाठयक्रम**
- **838 पृष्ठ**
- **कुल 6 पुस्तिकायें**
- **Guidance & Support from Our Experts**

Price of the Kit:
~~Rs. 4,000~~
Rs. 1,995/-
(Limited time Offer)

Buy Online

Order Online (100% Safe)

अन्य भुगतान विकल्प (Offline Payment Options)

50% OFF

CLICK HERE

Disclaimer: RRB EXAM PORTAL वेबसाइट किसी भी प्रकार से रेलवे भर्ती बोर्ड (RRB) के साथ संबद्ध नहीं है, रेलवे भर्ती बोर्ड एवं भारतीय रेलवे की आधिकारिक वेबसाइट पर जाने के लिए www.rrcb.gov.in पर विजिट करें |

Downloaded From: www.rrbexamportal.com COURTESY:RRB

Downloaded From: www.rrbexamportal.com

Consider the following information and answer questions based on it.

Seven students J, K, L, M, N, O and P are standing in a row, in random order, from left to right, such that –

1. P, O, K and N do not stand on any of the extreme ends.
2. J is to the immediate left of P and immediate right of O.
3. M is not at the center.
4. K is to the immediate right of N and immediate left of L.

SubQuestion No : 86

Q.86 Who stands fifth from the left of the row?

A. K
B. P
C. N
D. J

Question ID : **9888371428**
Status : **Answered**
Chosen Option : **2**

Ans
✔ 1. C
✘ 2. D
✘ 3. B
✘ 4. A

Q.87 What is the difference between the maturity value of two deposits of Rs.5,000 each invested for 2 years (i) at 5% simple interest and (ii) at the same interest compounded annually?

A. Rs. 11.00
B. Rs. 11.50
C. Rs. 12.00
D. Rs. 12.50

Question ID : **9888371394**
Status : **Answered**
Chosen Option : **4**

Ans
✘ 1. A
✘ 2. C
✘ 3. B
✔ 4. D

Q.88 The area of a trapezium is 18 sq.cm. Its height and base are 3 cm and 5 cm respectively. Find the length of the side parallel to the base.

A. 4 cm
B. 6 cm
C. 8 cm
D. 7 cm

Question ID : **9888371403**
Status : **Not Attempted**
Chosen Option : **--**

Ans
✘ 1. A
✘ 2. B
✔ 3. D
✘ 4. C

Q.89 There are ___ zones in Indian Railways.

A. 8
B. 18
C. 16
D. 12

Question ID : **9888371344**
Status : **Answered**
Chosen Option : **4**

Ans
1. B
2. D
3. A
4. C

Note: For this question, discrepancy is found in question/answer. So, This question is i gnored for all candidates.

Comprehension:

Downloaded From: www.rrbexamportal.com COURTESY:RRB

Downloaded From: www.rrbexamportal.com

The following table represents the category wise count of books in four local libraries.

Category	ABL	GHL	MNL	PQL
Self-help	150	170	200	200
Nonfiction	500	600	550	600
Fiction	750	610	700	600
Management	100	130	100	110
Comics	175	100	100	75
Technical	115	100	150	200

Consider the table and answer questions based on it.

SubQuestion No : 90

Q.90 The self-help books in library GHL is how much less than its fictional books?

Question ID : **9888371439**
Status : **Answered**
Chosen Option : **2**

A. 340
B. 430
C. 440
D. 330

Ans
✗ 1. B
✓ 2. C
✗ 3. D
✗ 4. A

Comprehension:

The following table represents the category wise count of books in four local libraries.

Category	ABL	GHL	MNL	PQL
Self-help	150	170	200	200
Nonfiction	500	600	550	600
Fiction	750	610	700	600
Management	100	130	100	110
Comics	175	100	100	75
Technical	115	100	150	200

Consider the table and answer questions based on it.

SubQuestion No : 91

Q.91 Which library has the highest total count of books?

Question ID : **9888371437**
Status : **Answered**
Chosen Option : **1**

A. ABL
B. GHL
C. MNL
D. PQL

Ans
✓ 1. C
✗ 2. B
✗ 3. D
✗ 4. A

Comprehension:

The following table represents the category wise count of books in four local libraries.

Category	ABL	GHL	MNL	PQL
Self-help	150	170	200	200
Nonfiction	500	600	550	600
Fiction	750	610	700	600
Management	100	130	100	110
Comics	175	100	100	75
Technical	115	100	150	200

Consider the table and answer questions based on it.

Downloaded From: www.rrbexamportal.com COURTESY:RRB

Downloaded From: www.rrbexamportal.com

SubQuestion No : 92

Q.92 The difference between the total number of nonfiction and management books of all four libraries is

A. 1850
B. 1810
C. 2250
D. 1800

Question ID : **9888371438**
Status : **Answered**
Chosen Option : **4**

Ans
✗ 1. A
✗ 2. C
✗ 3. D
✓ 4. B

Q.93 Evaluate: **(sinθ / cosθ) x (cotθ / cosecθ)**

A. cosθ
B. sinθ
C. tanθ
D. secθ

Question ID : **9888371405**
Status : **Answered**
Chosen Option : **1**

Ans
✗ 1. D
✗ 2. A
✓ 3. B
✗ 4. C

Q.94 **A statement followed by some conclusions are given below.**

Statement: Unlike Aryabhata, moon is a natural satellite of the Earth.

Conclusions:

I. Aryabhatta is not a satellite.
II. Moon is star and Aryabhatta is a satellite.

Find which of the given conclusions logically follow from the given statement.

A. Only conclusion I follows.
B. Only conclusion II follows.
C. Both I and II follow.
D. Neither I nor II follows.

Question ID : **9888371429**
Status : **Answered**
Chosen Option : **4**

Ans
✗ 1. B
✗ 2. C
✗ 3. A
✓ 4. D

Q.95 The recently approved, LIGO-India project, is related to

A. Research on use of solar energy
B. Research on laser technologies
C. Research on gravitational waves
D. Research on relocation of lions

Question ID : **9888371369**
Status : **Answered**
Chosen Option : **4**

Ans
✗ 1. D
✗ 2. B
✗ 3. A
✓ 4. C

Q.96

Question ID : **9888371430**
Status : **Answered**
Chosen Option : **1**

Downloaded From: www.rrbexamportal.com COURTESY:RRB

Downloaded From: www.rrbexamportal.com

Statements followed by some conclusions are given below.

Statements:

1. Medical profession has become the most unethical.
2. People are afraid of falling sick

Conclusions:

I. Medical is the only unethical profession.
II. Unethical people fall sick.

Find which of the given conclusions logically follow from the given statements.

A. Only conclusion I follows.
B. Only conclusion II follows.
C. Both I and II follow.
D. Neither I nor II follows.

Ans
✔ 1. D
✘ 2. C
✘ 3. A
✘ 4. B

Q.97 Name of the 8th UN Secretary General is

A. B. Ghali
B. Kofi A. Annan
C. Ban Ki-moon
D. Dr. Jim Yong Kim

Question ID : **9888371357**
Status : **Answered**
Chosen Option : **4**

Ans
✘ 1. D
✘ 2. A
✘ 3. B
✔ 4. C

Q.98 K walked at 3 kmph for a certain distance with L and thereafter at 6 kmph with M to cover a total distance of 27 km in 7 hours. Find the distance travelled with M.

A. 15 km
B. 12 km
C. 10 km
D. 9 km

Question ID : **9888371392**
Status : **Not Attempted**
Chosen Option : **--**

Ans
✔ 1. B
✘ 2. A
✘ 3. C
✘ 4. D

Q.99 Who is considered to be the 'father of modern genetics'?

A. Charles Darwin
B. Gregor Mendel
C. Alexander Fleming
D. Otto Hahn

Question ID : **9888371366**
Status : **Answered**
Chosen Option : **3**

Ans
✘ 1. A
✘ 2. C
✘ 3. D
✔ 4. B

Q.100 Name the country whose currency is not called 'Rupee'.

A. Nepal
B. Pakistan
C. Sri Lanka
D. Myanmar

Question ID : **9888371345**
Status : **Answered**
Chosen Option : **3**

Ans
✘ 1. A
✘ 2. B
✔ 3. D

Downloaded From: www.rrbexamportal.com COURTESY:RRB

Downloaded From: www.rrbexamportal.com

4. C

Downloaded From: www.rrbexamportal.com COURTESY:RRB

Downloaded From: www.rrbexamportal.com

RRB EXAMS
PRINTED STUDY NOTES

Railway Recruitment Board (RRB) NTPC Exams Study Kit	English	CLICK HERE
रेलवे भर्ती बोर्ड एनटीपीसी (NTPC) परीक्षा अध्ययन सामग्री	हिन्दी	CLICK HERE
RRB Loco Pilot (ALP) Exam Study Kit	English	CLICK HERE
रेलवे भर्ती बोर्ड लोको पायलट (ALP) परीक्षा अध्ययन सामग्री	हिन्दी	CLICK HERE
RRB Group-D Exam Study Kit	English	CLICK HERE
रेलवे भर्ती बोर्ड Group-D परीक्षा अध्ययन सामग्री	हिन्दी	CLICK HERE
Study Kit for RRB JE (Junior Engineer) Exam	English	CLICK HERE
आरआरबी जूनियर इंजीनियर परीक्षा (चरण -1) अध्ययन किट	हिन्दी	CLICK HERE
IAS EXAMS STUDY MATERIALS		
Study Kit for IAS (Pre) GENERAL STUDIES Paper-1 (GS)	English	CLICK HERE
Study Kit for IAS (Pre) CSAT Paper-2(Aptitude)	English	CLICK HERE
सामान्य अध्ययन (GS) प्रारंभिक परीक्षा (Pre) पेपर-1	हिन्दी	CLICK HERE
आई. ए. एस. (सी-सैट) प्रांरभिक परीक्षा पेपर -2	हिन्दी	CLICK HERE
Gist of NCERT Study Kit For UPSC Exams	English	CLICK HERE

Downloaded From: www.rrbexamportal.com COURTESY:RRB