Q1. An apple costs 16 cents and a peach costs 36 cents. The ratio of the cost of peach to the cost of an apple is

1. 9:5
2. 9:14
3. 4:9
4. 9:4

ANS:- a. 9:4

Q2. Two pipes can together fill a tank in 4 hours. One of them alone tkaes 10 hours to fill the tank. Find the time taken by the other pipe to fill the tank, if it's working alone.

5. 3/10 hours
6. 3/20 hours
7. 10/3 hours
8. 20/3 hours

ANS:- d. 20/3 hours

Q3.If Ms. P obtained a score of 492 out of 600 in a game, calculate her percentage of score in that game?

9. 86%
10. 89%
11. 82%
12. 94%

ANS:- c. 82%

WhatsApp/Telegram +91-7075632061

Q4. If the cost price of an article is Rs. 300 and the percent mark up is 20%. What is the marked price (in Rs)?

13. 310

14. 320

15. 360

16. 335

ANS:- c. 360

Q5. A pipe can empty a tank of capacity 32,0000 liters in 8 hours. In one hour how much quantity of water will flow away?

17. 3,000 liters

18. 6,000 liters

19. 4,000 liters

20. 5,000 liters

ANS:- 4,000 liters

Q6. If the average heights of 6 students is 130 cm. A new student of 116 cm joins, Calculate the new average including the heights of the new students.

21. 132 cm

22. 128 cm

23. 124 cm

24. 126 cm

ANS:- b. 128 cm

WhatsApp/Telegram +91-7075632061

Q7. At present A's age is 5 years. B's age is 7 years. what will be the average age of A and B after 4 years?

25. 11 years

26. 12 years

27. 8 years

28. 10 years

ANS:- d. 10 years

Q8.

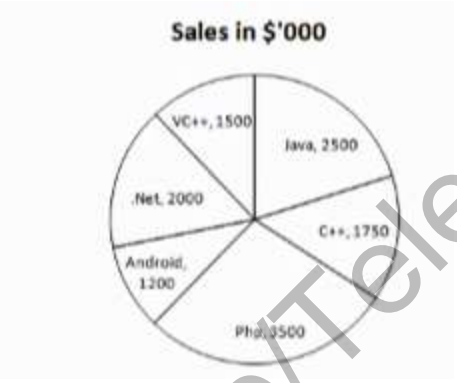

Direction: Answer the question based on the information given below.

'XYZ' Pvt. Ltd. a software company working on a different domain of tecnology. Sales of 'XYZ' from each domain are increasing by 10% every year. Following pie-chart gives domain wise details of sales in 2009-2010

Question: What is the ratio of sales value of Android in 2010-2011 to et in 2011-2012?

29. 3 : 5

30. 7 : 12

31. 5 : 9

32. 6 : 11

ANS:- Option 3

WhatsApp/Telegram +91-7075632061

Q9.

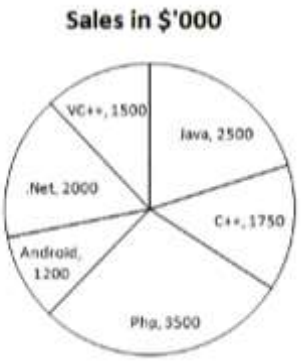

. **Direction**: Answer the question based on the information given below.

'XYZ' Pvt. Ltd. a software company working on a different domain of tecnology. Sales of 'XYZ' from each domain are increasing by 10% every year. Following pie-chart gives domain wise details of sales in 2009-2010

Question: What is the difference betwee the sales of Java in 2010-2011 and sales of Net in 2011-2012 (in $ 000)?

33. 330

34. 280

35. 550

36. 605

ANS:- Option 2

Q10. **Direction:** Study the following table and answer the questions given below it.

The following table gives information about the current market price, high and low price of 52 weeks and the dividend percentage for the selected companies.

WhatsApp/Telegram +91-7075632061

The Stock Market Data for Selected Companies				
Company	Current Market Price (Rs)	High Last 52 Weeks (Rs)	Low Last 52 Weeks (Rs)	Dividend (%)
SLT	6.90	23.00	6.00	25
SIF	16.00	61.21	15.00	29
WIP	12.50	17.00	10.00	20
INF	18.00	31.29	13.00	20
HFC	10.20	12.80	6.75	10
MAF	22.50	36.00	17.00	25

Question: The absolute difference in the 52-week high and low prices is the lowest for which of the company given in options?

37. SLT

38. MAF

39. WIP

40. HFC

ANS:- Option 1

Q11. **Direction:** Study the following table and answer the questions given below it.

The following table gives information about the current market price, high and low price of 52 weeks and the dividend percentage for the selected companies.

The Stock Market Data for Selected Companies				
Company	Current Market Price (Rs)	High Last 52 Weeks (Rs)	Low Last 52 Weeks (Rs)	Dividend (%)
SLT	6.90	23.00	6.00	25
SIF	16.00	61.21	15.00	29
WIP	12.50	17.00	10.00	20
INF	18.00	31.29	13.00	20
HFC	10.20	12.80	6.75	10
MAF	22.50	36.00	17.00	25

Question: How much per cent lower from the 52 week high is low price for INF (approximately)?

41. 58%

42. 61%

43. 62%

44. 66%

WhatsApp/Telegram +91-7075632061

ANS:- Option 2

Q12. **Direction:** Study the following table and answer the questions given below it.

The following table gives information about the current market price, high and low price of 52 weeks and the dividend percentage for the selected companies.

The Stock Market Data for Selected Companies				
Company	Current Market Price (Rs)	High Last 52 Weeks (Rs)	Low Last 52 Weeks (Rs)	Dividend (%)
SLT	6.90	23.00	6.00	25
SIF	16.00	61.21	15.00	29
WIP	12.50	17.00	10.00	20
INF	18.00	31.29	13.00	20
HFC	10.20	12.80	6.75	10
MAF	22.50	36.00	17.00	25

Question: The ratio of the 52 week high price to the current price is the second highest for which of the company given in option?

45. SLT

46. WIP

47. SIF

48. MAF

ANS:- Option 3

Q13.

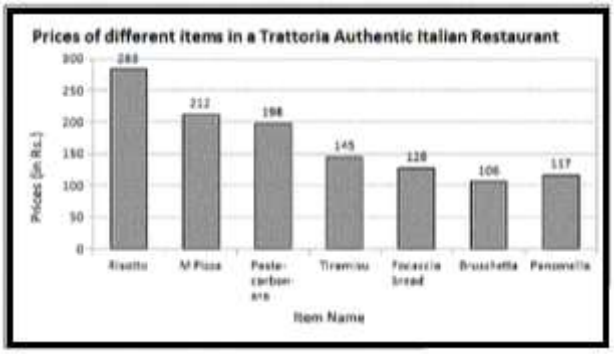

Direction for question: Read the following information and answer the question that follows.

The below graph provides the prices (in Rs) of different items in Trattoria Authentic Italian Resturant in Jaipur.

WhatsApp/Telegram +91-7075632061

Question: The price of Risotto is what percentage of price Bruschetta? (approximately)

49. 275.5%

50. 236.2%

51. 267%

52. 282.4%

ANS:- Option 2

Q14.

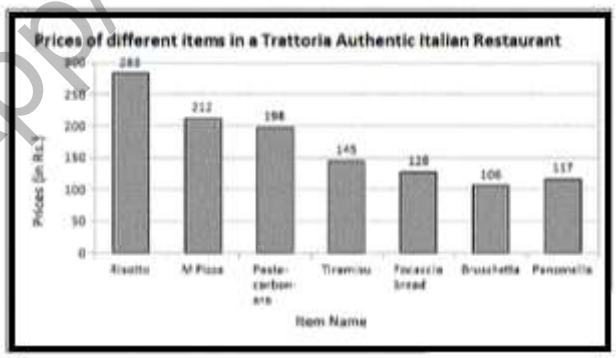

Direction for question: Read the following information and answer the questionn that follows.

The below graph provides the prices (in Rs) of different items in Trattoria Authentic Italian Resturant in Jaipur.

Question: What is the difference in price of four Focaccia bread and three Tiramisu?

53. Rs. 69

WhatsApp/Telegram +91-7075632061

54. Rs. 72

55. Rs. 75

56. Rs. 77

ANS:- 77 (Option d)

Q15.

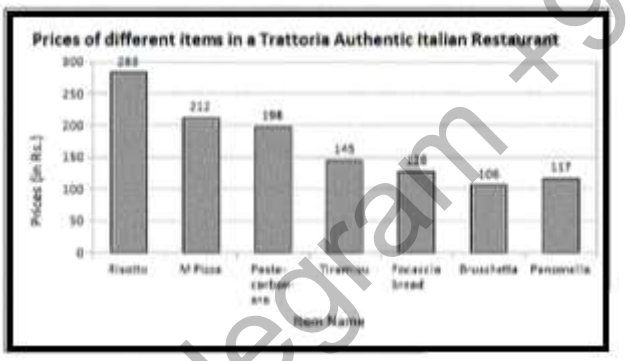

Q13. **Direction for question**: Read the following information and answer the questio that follows.

The below graph provides the prices (in Rs) of different items in Trattoria Authentic Italian Resturant in Jaipur.

Question: What is the average price of panzenella, Tiramisu ad Pasta carbonara (Apporox)?

57. Rs. 149.6

58. Rs. 153.3

59. Rs. 158.6

60. Rs. 163.3

ANS: 153.3 (option b)

WhatsApp/Telegram +91-7075632061

Q16. If 'A' is in West of 'B', who is in North of 'C' annd North of 'E''F' is in South-East of 'C'. Then find the direction in which 'A' is located with respectto the 'F'?

61. South-West

62. North

63. North-West

64. West

ANS:- South-West

Q17. Saranya started from school and walked towards West for 100 metres and reached Anupama's house to give her notes and then turned right and walked for another 100 metres to reach her house. If she did not go to Anupama's house, then what is the minimum distance she has to walk from school to reach her house and in which direction she has to walk?

65. 100 metres, North

66. 1002√ metres, North West

67. 2√ 100 metres, South West

68. 100 metres, South

ANS:- 100 metres, North

Q18.

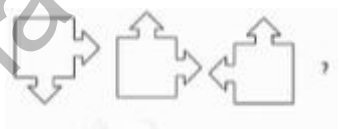

What will be the next figure in the above series?

WhatsApp/Telegram +91-7075632061

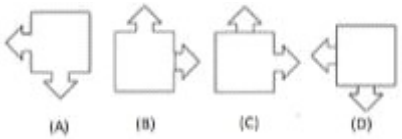

69. A

70. B

71. C

72. D

ANS:- A option

Q19.

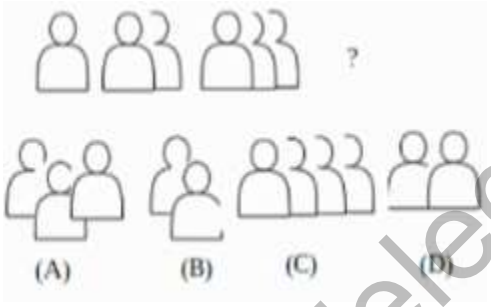

Which comes in the place of question mark?

73. A

74. B

75. C

76. D

ANS:- Option C

WhatsApp/Telegram +91-7075632061

Q20.

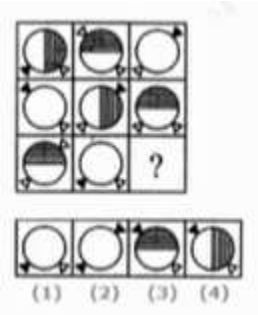

Which figure is next in the series?

77. (1)

78. (2)

79. (3)

80. (4)

ANS:- Option 4

Q21. If **NUMBER** coded as $*&#8 and **BELT** is coded as #82% then what is the code for BUTTER?

81. #8228@

82. #*%%8@

83. $*%%8@

84. #&%%2@

ANS:- Option B (#*%%8@)

Q22. In a certain code language **MANI** is written as #S&**CAMERA** is written as " How can we write **AMERICA** in that code?

85. #@%!&*#

WhatsApp/Telegram +91-7075632061

86. #@!&%$#

87. #$@!&%#

88. #$@!*&#

ANS:- Option A (#@%!&*#)

Q22. **Statement**: in the essay writing competition, most of the students write in English

Which of the following options can be concluded from the statement?

89. Some students write in English.

90. Mostly, it is students from English medium schools who appear in this competition

91. In this competition, no student writes in a language other than English

92. All the students who appear in this competition write essays in English.

ANS:- Option B

Q24. Statement A year after the fall of thestle insa, & had also changed its marketing and communications strategy by hiring Pete Blackunaw for the neve post of globial head of digital and social media. Mr Blackshen, a newcomer to hestle was recruitted to help provide a fresh perspective

Which of the following statements is/are the assumption

93. Nestle arned to package As communication sinartly atroes platforms

94. The new team will help to achieve business objectives by developing and executing proactive external and imernal communications and engagement programes

95. Only II

96. Only I

97. Both I and II

WhatsApp/Telegram +91-7075632061

98. Niether I nor II

ANS:- Option C

Q25. Global Warming is the term used to describe the gradual increase in the average temperature of the Earth's atmosphere and its oceans, a change that is believed to be permanently changing the Earth's climate

Which of the following statements support(s) the argument strongly

99. There is a great debate among many people, and sometimes in the news on whether global warrning is real

100. The average temperature of the Earth has risen between 0.4 and 08°C over the past 100 years.

101. The rising sea levels are due to the melting of the polar ice caps

102. Only I

103. I and III

104. Only II

105. II and III

ANS:- Option D

Q26. Statement: A large number of people in China ate diagnosed with the fatal Coronavirus.

Which of the suggested courses of action logically follow(s) for pursuing?

106. india should intensify measures to check passengers who have recently travelled to China, for the life threatening Coronavirus

107. Passengers travelling by train should be given training on how to tackle the virus

108. Only II

WhatsApp/Telegram +91-7075632061

109. Only I

110. Both I and II

111. Neither I nor II

ANS:- Option B

Q27. **Statement**: Should the government prohibit imports in India?

Which of the following statement(s), if true, weaken the above statement?

112. It is good for social, health, environment, wildlife and security concerns.

113. The government of India wants us to purchase products made in India so that Indian manufacturers make more profit

114. Free Market Policy is something that benefits everyone

115. Both I and III

116. Only III

117. Both I and II

118. I, II and III

ANS:- Option B

Q28. Harry is taller than Garry and Barry is shorter than Garry. Who is the tallest among them?

119. Garry

120. Harry

121. Barry

122. Cannot be determined

WhatsApp/Telegram +91-7075632061

ANS:- Option B Harry

Q29. Sumal got more marks than Vimal and Kamal got less marks than Vimal. Who got the highest mark among them?

123. Sumal

124. Kamal

125. Vimal

126. Cannot be determined

ANS:- Option A Sumal

Q30. Among four friends, one of them is Gohar. Anil got more marks than only one friend. And Punit got less marks than only one friend, who is not Hari, then which of the following statement is correct?

127. Punit got the third highest marks among them.

128. Hari got the highest marks.

129. Gohar's rank is two positions better than Anil.

130. Anil got the second highest marks.

ANS:- Option D

Q31. Choose the option that meaningfully completes the sentence.

Under the Lemming effect, people exhibit a certain kind of behaviour for _____ other than the fact that a majority of their peers do so.

131. no reason

WhatsApp/Telegram +91-7075632061

132. some reason

133. any reasons

134. the only reason

ANS:- Option A (no reason)

Q32. Choose the option that meaningfully completes the sentence.

Would you be able to offer_____ help in guiding me through this process?

135. little

136. fewer

137. few

138. some

ANS:- Option D (some)

Q33. Choose the option that meaningfully completes the sentence.

_____ students have written an e-mail.

139. Each

140. Every

141. The

142. Them

ANS:- Option C (The)

WhatsApp/Telegram +91-7075632061

Q34. Out of the four underlined phrases marked (A), (B), (C) and (D), choose the phrase which is wrong or inappropriate in the context of the sentence.

Do not take things that don't belongs to you (A) without permission. This includes office supples, (B) food of the refrigerator, (C) or other items in the (D) office.

143. A

144. B

145. C

146. D

ANS:- Option C

Q35. Out of the four underlined phrases marked (A), (B), (C) and (D) choose the phrase which is wrong or inappropriate in the context of the sentence.

That whole matter (A) is still (B) a too very much (C) under investigation (D)

147. A

148. B

149. C

150. D

ANS:- Option C

Q36. Out of the four underlined phrases marked (A), (B), (C) and (D) choose the phrase which is wrong or inappropriate in the context of the sentence.

If he were not (A) get back on the road (B) soon, he would (C)be late for his appointment (D)

151. A

152. B

153. C

WhatsApp/Telegram +91-7075632061

154. D

ANS:- Option A

Q37. **Direction**: Identify if the underlined part in the below sentence is incorrect. If yes, choose the option which makes the sentence grammatically correct, if no, choose the option that is the same as the underlined part.

I do not <u>belive upon</u> anyone at the first meeting, especially in business.

155. believe upon

156. believe into

157. believe

158. believe in

ANS:- Option C (believe)

Q38. **Direction**: Identify if the underlined part in the below sentence is incorrect. If yes, choose the option which makes the sentence grammatically correct, if no, choose the option that is the same as the underlined part.

Love is sacred but <u>but love of the mother</u> is the most sacred.

159. but love of the mother

160. but love of mothers

161. but the love of the mother

162. love of the mother

ANS:- Option B

WhatsApp/Telegram +91-7075632061

Q39. Choose the option with the correct punctuation.

163. The boys however, had a completely different opinion.

164. The boys, however, had a completely different opinion.

165. The boys, however had a completely different opinion.

166. The boys however had a completely different opinion.

ANS:- Option B

Q40. Choose the option with the correct punctuation.

167. "The engine needs a change of oil" the mechanic told me.

168. "The engine need's a change of oil," the mechanic told me

169. "The engine needs a change of oil, "the mechanic told me.

170. "The engine needs a change of oil", the mechanic told me.

ANS:- Option D

Q41. Direction Out of the words/phrases given below, the position of T is fixed. Choose the most logical order of the remaining words/phrases to construct a coherent sentence.

1. Dolphins are

P. righly social animals, often

Q. greatly between species and locations

WhatsApp/Telegram +91-7075632061

R. dozen individuals, though

S. pod sizes and structures vary

T. living in pods of up to a

171. PORST

172. ORSTP

173. PTRSQ

174. SRTOP

ANS:- Option C (PTRSQ)

Q42. Choose the most logical order of the given sentences to construct a coherent paragraph

175. Their views are often diametrically opposed to that of the older generation, often en variance with any views held by anybody else.

176. With the burgeoning of the wired world, the workplace is bulging with young and brilliant princes of panache.

177. Despite this, they have become invaluable to the IT-driven economy of today

178. Their talent is packed with potential, having amassed skills in technical areas today often before they have cleared their teens.

179. The challenge is to source, hire, deploy and bind them to the organization with hoops of steel.

180. DACBE

181. BCDEA

182. BDACE

183. DEBAC

ANS:- Option C

WhatsApp/Telegram +91-7075632061

Q43. **Direction**: Read the passage given below and answer the question(s) that follow(s)

in March 2015 Elizabeth Uvebirené had a brainwave that a less determined 22-year old might have dismissed as a water-cooler pipe dream. It was ignited by a book by Sheryl Sandberg. "I'd always devoured self-help books growing up - books like Lean In," says Uviebinene. "These were written by white women and were great but they didn't have the added complexities of now to be a black woman and get ahead. It was like we didn't exist in these books. Sandberg had one chapter in her follow-up bock [Option B] about a black woman's experience and it sparked something in me. A need for a sisterhood-I wanted to bottle it."

The bottling, she thought, would come in the form of a book - a bible no less - to offer black teenagers and women the kind of advice she would have lived to have received growing up, to help navigate her way to a bigger, freer life. The problem was that she was a marketing manager and not a writers. So the perfect person to write it, she decided was her best friend, Yomi Adegoke, then also 22 and working at Channel 4. "Because Yomi's a journalist, I thought she would write it and I would market, it," says Uviebinene. "But the sold the idea back to me to both write it together" So that's what they did. It did not matter that they were both working long hours in higly competitive careers - they wrote every evening and weekend for the next year, Nor that neither hard written a book before - they simply googled "how to write a book" and set up focus groups with friends to discover the breadth of what they needed to research.

Question: Which of the following is true about Elizabeth and Yomi?

184. Elizabeth and Yomi had written books before.

185. Elizabeth and Yomi had written some unworthy papers.

186. Elizabeth and Yomi had depended on Google for their earlier works.

187. Elizabeth and Yomi had not written books before.

ANS:- Option D

Q44. **Direction**: Read the passage given below and answer the question(s) that follow(s)

in March 2015 Elizabeth Uvebirené had a brainwave that a less determined 22-year old might have dismissed as a water-cooler pipe dream. It was ignited by a book by Sheryl Sandberg. "I'd always devoured self-help books growing up - books like Lean In," says Uviebinene. "These were written by white women and were great but they didn't have the added complexities of now to be a black woman and get ahead. It was like we didn't exist in these books. Sandberg had one chapter in her follow-up bock [Option B] about a black woman's experience and it sparked something in me. A need for a sisterhood-I

WhatsApp/Telegram +91-7075632061

wanted to bottle it."

The bottling, she thought, would come in the form of a book - a bible no less - to offer black teenagers and women the kind of advice she would have lived to have received growing up, to help navigate her way to a bigger, freer life. The problem was that she was a marketing manager and not a writers. So the perfect person to write it, she decided was her best friend, Yomi Adegoke, then also 22 and working at Channel 4. "Because Yomi's a journalist, I thought she would write it and I would market, it," says Uviebinene. "But the sold the idea back to me to both write it together" So that's what they did. It did not matter that they were both working long hours in higly competitive careers - they wrote every evening and weekend for the next year, Nor that neither hard written a book before - they simply googled "how to write a book" and set up focus groups with friends to discover the breadth of what they needed to research.

Question: Which of the following fields does Elizabeth cosider herself good at?

188. Marketing

189. Writing

190. Googling

191. Setting up focus groups

ANS:- Option A

Q45. **Direction**: Read the passage given below and answer the question(s) that follow(s)

in March 2015 Elizabeth Uvebirené had a brainwave that a less determined 22-year old might have dismissed as a water-cooler pipe dream. It was ignited by a book by Sheryl Sandberg. "I'd always devoured self-help books growing up - books like Lean In," says Uviebinene. "These were written by white women and were great but they didn't have the added complexities of now to be a black woman and get ahead. It was like we didn't exist in these books. Sandberg had one chapter in her follow-up bock [Option B] about a black woman's experience and it sparked something in me. A need for a sisterhood-I wanted to bottle it."

The bottling, she thought, would come in the form of a book - a bible no less - to offer black teenagers and women the kind of advice she would have lived to have received growing up, to help navigate her way to a bigger, freer life. The problem was that she was a marketing manager and not a writers. So the perfect person to write it, she decided was her best friend, Yomi Adegoke, then also 22 and working at Channel 4. "Because Yomi's a journalist, I thought she would write it and I would market, it," says Uviebinene. "But the sold the idea back to me to both write it together" So that's what they did. It did not matter that they were both working long hours in higly competitive careers - they wrote every evening and weekend for the next year, Nor that neither hard written a book before - they simply googled "how to write a book" and set up focus groups with friends to discover the breadth of what they needed to research.

WhatsApp/Telegram +91-7075632061

Question: In Elizabeth's opinion, Sheryl's self-help books _____

192. were not comprehensive

193. were comprehensive

194. were not comprehensible

195. are found inspiring by black women

ANS:- Option A

Q1. Sushmita bought a painting for Rs. 10,598. she sold it for Rs. 9,487. What is the amount she lost on that painting?

1. Rs. 1,111
2. Rs. 1,121
3. Rs. 991
4. Rs. 1,100

ANS:- Option 1 (1,111)

Q2. If the average height of 6 students is 130 cm. A new student of 116 cm joins, Calculate the new average including the height of the new student.

5. 132 cm
6. 128 cm
7. 124 cm
8. 126 cm

ANS:- 128 cm

WhatsApp/Telegram +91-7075632061

Q3. What is the value of 10% of 20% of 30% of 125?

9. 1/2
10. 1/4
11. 3/4
12. 2/3

ANS:- ¾ (Option 3)

Q4. If Ms. P obtained a score of 492 out of 600 in a game, calculate her percentage of score in that game?

13. 86%
14. 89%
15. 82%
16. 94%

ANS:- 24 (Option 2)

Q5. What is the smallest number which has exactly 8 factors?

17. 16
18. 24
19. 30
20. 64

WhatsApp/Telegram +91-7075632061

ANS:- Option 1

Q6. The number A is 25% more than B. Find the ratio of A to (A + B)

21. 4 : 3

22. 3 : 2

23. 5 : 9

24. 5 : 7

ANS:- 360 rs (option 3)

Q7. If the cost price of an article is Rs. 300 and the percent mark up is 20%. What is the marked price (in Rs)?

25. 310

26. 320

27. 360

28. 335

ANS:- Option 2

Q8.

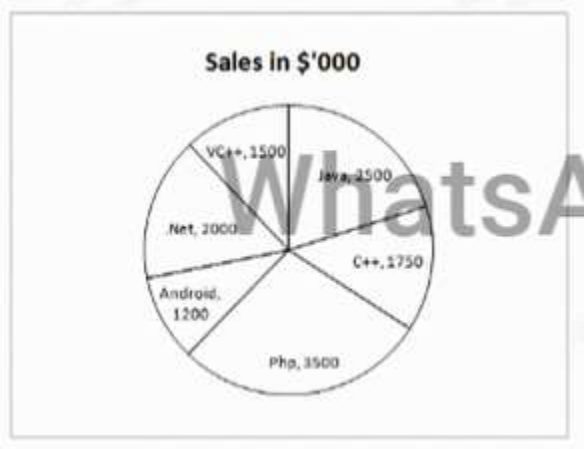

Direction: Answer the question based on the information given below:

XYZ Pvt. Ltd a software company working on different domain of technology Sales of "XYZ" from each domain are increasing by 10% every year. Following pie-chart gives domain wise details of sales in 2009-

WhatsApp/Telegram +91-7075632061

2010.

Question: What is the ratio of sales value of Android in 2010-2011 to Net in 2011-2012?

29. 3 : 5

30. 7 : 12

31. 5 : 9

32. 06 : 11

ANS:- Option 3

Q9.

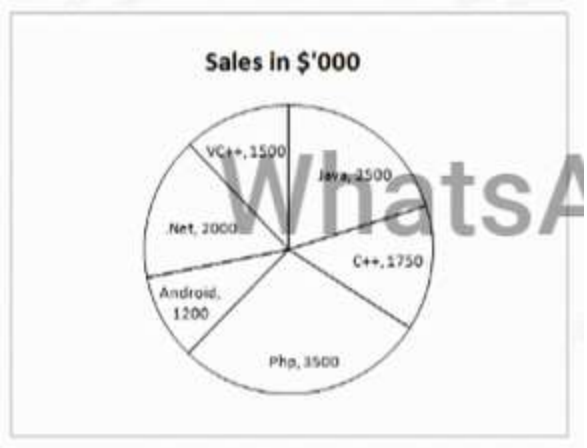

Direction: Answer the question based on the information given below:

XYZ Pvt. Ltd a software company working on different domain of technology Sales of "XYZ" from each domain are increasing by 10% every year. Following pie-chart gives domain wise details of sales in 2009-2010.

WhatsApp/Telegram +91-7075632061

Question: What is the difference between the sales of Java in 2010-2011 ad sales of Net in 2011-2012 (in $ 000)?

33. 330

34. 280

35. 550

36. 605

ANS:- Option 3

Q10. **Direction**: Read the following information carefully and answer the questions that follows

The table shows monthly sales of the cars of five types(A, B, C, D, E) of five automobile shops.

Type	Automobile Shops				
	P	Q	R	S	T
A	1250	3500	1360	2240	210
B	2100	3080	3700	4200	920
C	3400	4400	4860	4860	4700
D	900	680	700	1120	600
E	300	440	1200	1250	280

Question: Which shop has the lowest sales of both type B and type F is compared to other shops?

37. P

38. Q

WhatsApp/Telegram +91-7075632061

39. R

40. T

ANS:- Option 1

Q11. **Direction**: Read the following information carefully and answer the questions that follows

The table shows monthly sales of the cars of five types(A, B, C, D, E) of five automobile shops.

Type	Automobile Shops				
	P	Q	R	S	T
A	1250	3500	1360	2240	210
B	2100	3080	3700	4200	920
C	3460	4400	4860	4860	4760
D	900	680	700	1120	600
E	300	440	1200	1250	280

Question: Which shop has a share of 15% sales of the total type D sold by all the shops?

41. P

42. Q

43. R

44. T

ANS:- Option 3

Q12. **Direction**: Read the following information carefully and answer the questions that follows

The table shows monthly sales of the cars of five types(A, B, C, D, E) of five automobile shops.

WhatsApp/Telegram +91-7075632061

Type	Automobile Shops				
	P	Q	R	S	T
A	1250	3500	1360	2240	210
B	2100	3080	3700	4200	920
C	3460	4400	4860	4860	4700
D	900	680	700	1120	600
E	300	440	1200	1250	280

Question: Which shop has the highest sale of cars of all types?

45. P

46. Q

47. R

48. T

ANS:- Option 4

Q13.

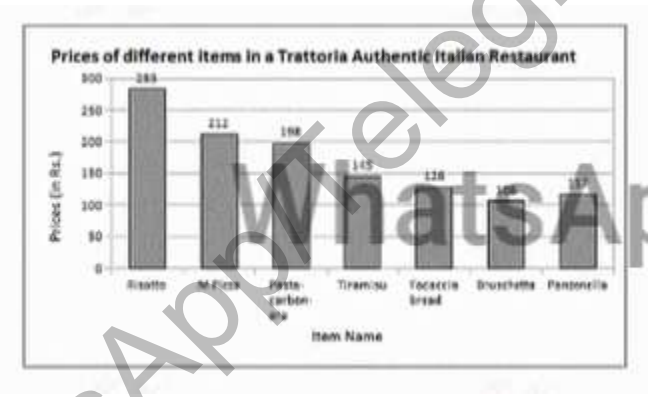

Directions for question: Read the following information and answer the question that follows.

The below graph provides the prices (in Rs) of different items in Trattoria Authentic Italian Restaurant in Jaipur

Question: The price of Risotto is what percentage of price of Bruschetta? (approximately)

49. 275.5%

50. 236.2%

51. 267%

52. 282.4%

WhatsApp/Telegram +91-7075632061

ANS:- Option 1

Q14.

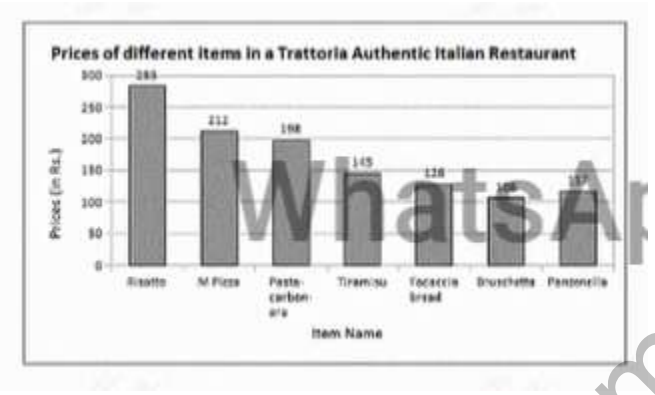

Directions for question: Read the following information and answer the question that follows.

The below graph provides the prices (in Rs) of different items in Trattoria Authentic Italian Restaurant in Jaipur

Question: What is the difference in prices of four Focaccia bread and three Tiramisu?

53. Rs. 69

54. Rs. 72

55. Rs. 75

56. Rs. 77

ANS:- 77 (option 4)

Q15.

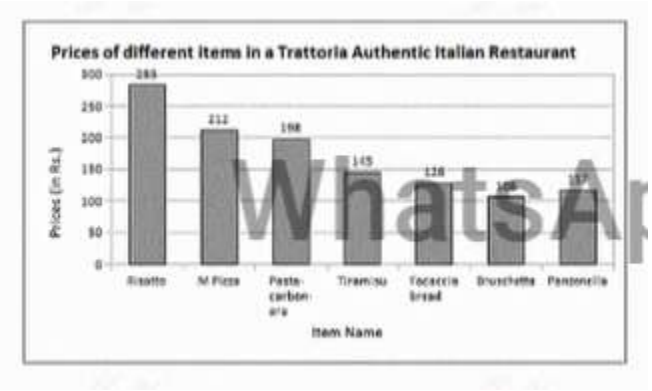

Directions for question: Read the following information and answer the question that follows.

The below graph provides the prices (in Rs) of different items in Trattoria Authentic Italian Restaurant in Jaipur

WhatsApp/Telegram +91-7075632061

Question: What is the average price of penzenella. Tiramisu and Pasta carbonara (Apporox)?

57. Rs. 149.6

58. Rs. 153.3

59. Rs. 158.6

60. Rs. 163.3

ANS:- 153.3 (Option 2)

Q16. If 'A' is in West of 'B', who is in North of 'C' , 'D' is in North-East of 'C' and North of 'E' , 'F' is in South-East of 'C'. Then find the direction in which 'A' is located with respect to the 'F'?

61. South-West

62. North

63. North-West

64. West

ANS:- South West

Q17. Which of the following will come in place of the question mark (?) in the following sequence so that it completes the sequence?

WhatsApp/Telegram +91-7075632061

NBD, ODG, PFJ, QHM, (?)

65. RKO

66. RIP

67. RIQ

68. RJP

ANS:- RJP (option 4)

Q18.

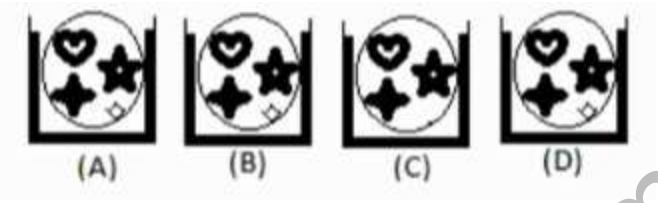

Spot the odd one out?

69. A

70. B

71. C

72. D

ANS:- Option C

Q19.

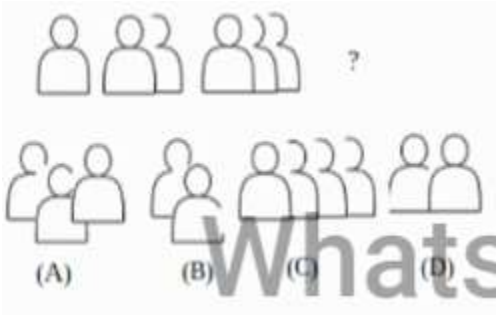

Which comes in the place of question mark?

WhatsApp/Telegram +91-7075632061

73. A

74. B

75. C

76. D

ANS:- Option C

Q20.

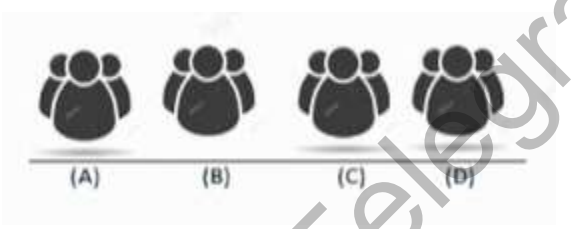

Spot the odd one out.

77. A

78. B

79. C

80. D

ANS:- Option B

Q21. if **NUMBER** is coded as $*&#8@ and **BELT** is coded as #82% then what is the code for **BUTTER**?

WhatsApp/Telegram +91-7075632061

81. #8228@

82. #*%%8@

83. $*%%8@

84. #&%%2@

ANS:- Option B (#*%%8@)

Q22. Answer the questions based on the information given below

Consider the following six step process

Step (1): Divide by 3

Step (2): If greater than 25. go to Step (4) and continue from there: otherwise proceed to Step (3)

Step (3): Add 5

Step (4): Multiply with 4

Step (5): If less than 100 multiply with 2 otherwise proceed to step (6)

Step (6): Subtract 60

If the input value 84 then what will be final result?

85. 64

86. 56

87. 48

88. 52

ANS:- Option 4 (52)

Q23. Global Warming is the term used to describe the gradual increase in the average temperature of the Earth's atmosphere and its oceans, a change that is believed to be permanently changing the Earth's

WhatsApp/Telegram +91-7075632061

climate

Which of the following statements support(s) the argument strongly?

I. There is a great debate among many people, and sometimes in the news, on whether global warming is real.

II. The average temperature of the Earth has risen between 0.4 and 0.8 °C over the past 100 years.

III. The rising sea levels are due to the melting of the polar ice caps.

89. Ony I

90. I and III

91. Only II

92. II and III

ANS:- Option 4

Q24. Statement: Should the government prohibit imports in India?

Which of the following statement(s), if true, weaken the above statement?

I. It is good for social, health, environment wildlife and security concerns.

II. The government of India wants us to purchase products made in India so that Indian manufacturers make more profit.

III. Free Market Policy is something that benefits everyone.

93. Both I and III

94. Only III

95. Both I and II

96. I,II and III

ANS:- Option B

WhatsApp/Telegram +91-7075632061

Q25. Statement: A year after the fall of Nestle India. it had also ithanged its marketing and communications strategy by hining Fete Blackshaw for the new post of ginbal head of digital and social medis te Blackshaw, a newcomer to Nestle, was recruited to help provide a fresh perspective

Which of the following statements is/are the assumption(s)?

I.Nestle aimed to package es communication smartly across platforms

II.The new team will help to achieve business objectives by developing and executing proactive external and internal communications and engagement programmes.

97. Only II

98. Only I

99. Both I and II

100. Neither I nor II

ANS:- Option C

Q26. If government schools start appointing only PGTs, then most of the candidates preparing for the TET exam will be disappointed. Such a reduction in the number of candidates will increase the chances for PG candidates.

On which of the following assumptions does the conclusion drawn in the 1st sentence depend?

101. The school authorities will definitely take this decision.

102. Lesser number of PG candidates apply for the TET exam.

103. Most candidates taking the TET exam have not done PG.

104. A PG degree is imperative for a teaching career.

ANS:- Option B

WhatsApp/Telegram +91-7075632061

Q27. **Statement**: A large number of people in China are diagnosed with the fatal Coronavirus.

Which of the suggested courses of action logically follow(s) for pursuing?

(I) India should intensify measures to check passengers who have recently travelled to China, for the life threatening Coronavirus

(II) Passengers travelling by train should be given training on how to tackle the virus.

105. Only II

106. Only I

107. Both I and II

108. Neither I nor II

ANS:- Option B

Q28. In a five-storied building, where the topmost floor is numbered as 5 Megha lives on the 3rd floor and Kajal lives two floors below her Nitin lives just above Jishnu. Which floor does Jistinu live in?

109. 2nd

110. 4th

111. 5th

112. 1st

ANS:- Option B (4th floor)

Q29. Harry is taller than Garry and Barry is shorter than Garry. Who is the tallest among them?

113. Garry

114. Harry

WhatsApp/Telegram +91-7075632061

115. Barry

116. Cannot be determined

ANS:- Option B (Harry)

Q30. Among four friends, one of them is Gohar Anil got more marks than only one friend. And Punit got less marks than only one friend, who is not Han, then which of the following statement is correct?

117. Punit got the third highest marks among them.

118. Hari got the highest marks.

119. Gohar's rank is two positions better than Anil

120. Anil got the second highest marks.

ANS:- Option D

Q31. Choose the option that meaningfully completes the sentence.

Having graduated from a prestigious law school sne embarked _____ a career in law

121. in

122. on

123. at

124. towards

ANS:- Option D

WhatsApp/Telegram +91-7075632061

Q32. Choose the option that meaningfully completes the sentence.

_____ students have written an e-mail

125. Each

126. Every

127. The

128. them

ANS:- Option C (the students)

Q33. Choose the option that meaningfully completes the sentence.

Would you be able to offer helo in guiding me through this process?

129. little

130. fewer

131. few

132. some

ANS:- Some

Q34. Out of the four underlined phrases marked (A), (B) (C) and (D), choose the phrase which is wrong or inappropriate in the context of the sentence.

His secretary <u>told me</u> (A) that she was <u>unable to tell us when</u> (B) her boss <u>would return back</u> (C) <u>from</u> (D) London.

133. A

WhatsApp/Telegram +91-7075632061

134. B

135. C

136. D

ANS:- Option B

Q35. Out of the four underlined phrases marked (A), (B), (C) and (D), choose the phrase which is wrong or inappropriate in the context of the sentence.

As they (A) continued the journey, Mr. S **was clearly, getting tired** (B) but the family **having function attend on** (C) **the next day** (D)

137. A

138. B

139. C

140. D

ANS:- Option C

Q36. Out of the four underlined phrases marked (A), (B) (C) and (D), choose the phrase which is wrong or inappropriate in the context of the sentence

If he **were not** (A) get back **on the road** (B) soon, **he would** (C) be late **for his appointment** (D)

141. A

142. B

143. C

144. D

WhatsApp/Telegram +91-7075632061

ANS:- Option A

Q37. **Direction**: Identify if the underlined part in the below sentence is incorrect. If yes, choose the option which makes the sentence grammatically correct if no, choose the option that is the same as the underlined part

<u>They gossiped</u> about many things at lunch, they always have notorious things to say about their colleagues

145. They gossiped

146. They gossip

147. They will gossip

148. Although they gossip

ANS:- Option B

Q38. **Direction**: Identify if the underlined part in the below sentence is incorrect. If yes, choose the option which makes the sentence grammatically correct if no, choose the option that is the same as the underlined part.

I do not <u>believe upon</u> anyone at hte first meeting, especially in business.

149. believe upon

150. believe into

151. believe

152. believe in

ANS:- Option C

WhatsApp/Telegram +91-7075632061

Q39. Choose the option with the correct punctuation

153. The boys however, had a completely different opinion.

154. The boys, however, had a completely different opinion.

155. The boys, however had a completely different opinion.

156. The boys however tad a completely different opinion.

ANS:- Option B

Q40. Choose the cotion with the correct punctuation.

157. I can't go out tonight, I'm running a marathon tomorrow.

158. I can't go out tonight I'm running a marathon tomorrow.

159. I can't go out tonight, I'm running a marathon tomorrow.

160. I can't go out tonight I'm running a marathon tomorrow.

ANS:- Option C

Q41. **Direction**: Out of the words/phrases given below, the position of 1 is fixed Choose the most logical order of the remaining words/phrases to construct a coherent sentence

1. Franklin Roosevelt

P. in 1928

Q. as the governor

R. of New York

WhatsApp/Telegram +91-7075632061

S. was elected

161. PORS

162. SORP

163. RPSO

164. SRPO

ANS:- SQRP (option B)

Q42. Choose the most logical order of the given sentences to construct a coherent paragraph.

A The stump is about 2 feet in diameter at the waterline and stands approximately 4 feet above the water. Its surface has been bleached white by the elements.

B. Fontinalis, a moss present in the waters of Crater Lake at a depth of 394 feet, also grows on the Old Man of the Lake, the only place the moss is found near the surface.

C. The Old Man of the Lake is a 30-foot tall tree stump, most likely a hemlock, that has been boobing vertically in Oregon's Crater Lake since at least 1896

D. The exposed end of the floating tree is splintered and worn but wide and budyaat enough to support a person's weight

165. CARD

166. BDAC

167. BACD

168. CADB

ANS:- Option B

Q43. **Direction**: React the passage given below and answer the question that follows. There may be

WhatsApp/Telegram +91-7075632061

more than one question(s) based on the below passage

There was once in the country of Allfbay, a sad city, the saddest of cites a city so runously sad that it had forgotten its name. it stood by a mournful sea full of glumfish, which were so miserable to eat that they made people belch with melancholy even though the skies were blue

In the north of sad city stood might factories in which (so I'm told) sadness was actually manufactured packaged and sent all over the world, which never seemed to get enough of it. Black smoke pored out of the chimineys of the sadness factories and hung over the city like bad news.

And in the deaths of the city beyond an old zone of ruined buildings that looked the broken hearts, there lived a happy young fellow by the name of horoun, the only child of the story teller Rashid khalifa, whose cheerfulness was famous throughout that unhappy metropolis, and whose never-ending stream of tall, short and winding tales had earned him not one but two nick names. To his admirer's he was Rashid the Ocean of Notions, as stuffed with cheery stories as the sea of glumfish, but to his jealous rivals he was the Shah of Blah. To his wife. Soraya. Rashid was for many years as loving husband as anyone could with for and during this years Haroun grew up in home in which instead misery and frowns, he had his father's ready laughter and his mother sweet voice raised in song

Question: What is manufacture in the city?

169. Black smoke

170. Melanocytes

171. Sadness

172. Cheerfulness

ANS:- Option C

Q44. **Direction**: React the passage given below and answer the question that follows. There may be more than one question(s) based on the below passage

There was once in the country of Allfbay, a sad city, the saddest of cites a city so runously sad that it had forgotten its name. it stood by a mournful sea full of glumfish, which were so miserable to eat that they made people belch with melancholy even though the skies were blue

In the north of sad city stood might factories in which (so I'm told) sadness was actually manufactured

WhatsApp/Telegram +91-7075632061

packaged and sent all over the world, which never seemed to get enough of it. Black smoke pored out of the chimineys of the sadness factories and hung over the city like bad news.

And in the deaths of the city beyond an old zone of ruined buildings that looked the broken hearts, there lived a happy young fellow by the name of horoun, the only child of the story teller Rashid khalifa, whose cheerfulness was famous throughout that unhappy metropolis, and whose never-ending stream of tall, short and winding tales had earned him not one but two nick names. To his admirer's he was Rashid the Ocean of Notions, as stuffed with cheery stories as the sea of glumfish, but to his jealous rivals he was the Shah of Blah. To his wife. Soraya. Rashid was for many years as loving husband as anyone could with for and during this years Haroun grew up in home in which instead misery and frowns, he had his father's ready laughter and his mother sweet voice raised in song.

Question: Who, in the story is the shah of blah?

173. Soraya

174. Rashid

175. Haroun

176. Alifbay

ANS:- Option B (Rashid)

Q45. **Direction**: React the passage given below and answer the question that follows. There may be more than one question(s) based on the below passage

There was once in the country of Allfbay, a sad city, the saddest of cites a city so runously sad that it had forgotten its name. it stood by a mournful sea full of glumfish, which were so miserable to eat that they made people belch with melancholy even though the skies were blue

In the north of sad city stood might factories in which (so I'm told) sadness was actually manufactured packaged and sent all over the world, which never seemed to get enough of it. Black smoke pored out of the chimineys of the sadness factories and hung over the city like bad news.

And in the deaths of the city beyond an old zone of ruined buildings that looked the broken hearts, there lived a happy young fellow by the name of horoun, the only child of the story teller Rashid khalifa, whose cheerfulness was famous throughout that unhappy metropolis, and whose never-ending stream of tall, short and winding tales had earned him not one but two nick names. To his admirer's he was Rashid the Ocean of Notions, as stuffed with cheery stories as the sea of glumfish, but to his jealous rivals he was

WhatsApp/Telegram +91-7075632061

the Shah of Blah. To his wife. Soraya. Rashid was for many years as loving husband as anyone could with for and during this years Haroun grew up in home in which instead misery and frowns, he had his father's ready laughter and his mother sweet voice raised in song.

Question: What according to the passengers are broken hearts?

177. Ruined buildings

178. City of Alibay

179. People of the sad city

180. The family members of Haroun

ANS:- Option A (Ruined buildings)

Q1. Two pipes can together fill a tank in 4 hours. One of them alone takes 10 hours to fill the tank. Find the time taken by the other pipe to fill the tank, if it's working alone

1. 3/10 hours
2. 3/20 hours
3. 10/3 hours
4. 20/3 hours

ANS:- Option D (20/3 hours)

Q2. Four bells toll at intervals of 10, 15, 20 and 30 sec respectively. If they toll together at 10:32 am. then at what time between 11:20 am and 11:25 am. will they toll together again?

5. 11:21 a.m
6. 11:22 a.m
7. 11:23 a.m
8. All of the given options

WhatsApp/Telegram +91-7075632061

ANS:- Option A (11:21 am)

Q3. What is the smallest number which has exactly 8 factors?

9. 16
10. 24
11. 30
12. 64

ANS:- Option C (30)

Q4. If Ms. Pobtained a score of 492 out of 600 in a game, calculate her percentage of score in that game?

13. 86%
14. 89%
15. 82%
16. 94%

ANS:- Option C (82%)

Q5. What is value of 10% of 20% of 30% of 1257

17. 1/2
18. 1/4

WhatsApp/Telegram +91-7075632061

19. 3/4

20. 2/3

ANS:- Option C (3/4)

Q6. If P is riding his bike at the speed of 60 kmph, then in how many hours will he cover a distance of 540 km?

21. 9 hours

22. 8 hours

23. 10 hours

24. 12 hours

ANS:- Option A (9 hours)

Q7. Sushmita bought a painting for Rs 10,598. She sold it for Rs. 9.487. What is the amount she lost on that painting?

25. Rs. 1,111

26. Rs. 1,121

27. Rs. 991

28. Rs. 1,100

ANS:- Option A (1,111)

WhatsApp/Telegram +91-7075632061

Q8.

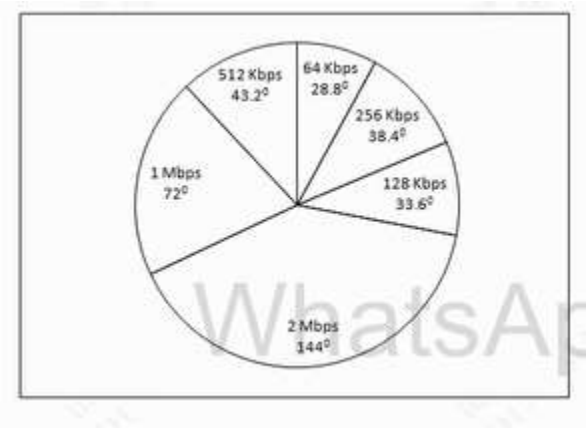

Direction: The question is based on the pie chart given below

Share of Revenue obtained from each type (by capacity) of connection sold by VSNL out of total revenue of VSNL from sales of connections (for the year 2001).

Total Revenue from sale of connections by VSNL in 2001 = Rs. 15 lakh

Total number of connections = 10000

Question: If VSNL's revenue from sales of 1 Mbps-connections in 2000 was Rs. 220,000, then what is the percentage increase in the same from 2000 to 2001

29. 36.36%

30. 33,33%

31. 28.56%

32. 23.21

ANS:- Option A (36.36%)

Q9.

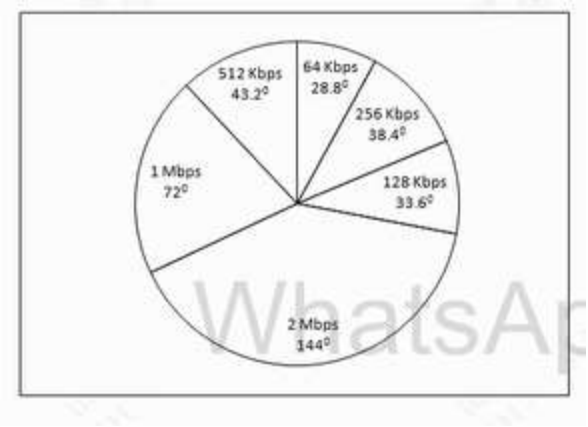

Direction: The question is based on the pie chart given below

Share of Revenue obtained from each type (by capacity) of connection sold by VSNL out of total revenue of VSNL from sales of connections (for the year 2001).

WhatsApp/Telegram +91-7075632061

Total Revenue from sale of connections by VSNL in 2001 = Rs. 15 lakh

Total number of connections = 10000

Question:VSNL's revenue from 2 Mbps connection is what percentage of the revenue from 512 Kbps connections in 2000 given that the revenue from 2 Mbps connections has increased by 25% and that of 512 Kbps by 20% from 2000 to 2001?

33. 220%

34. 320%

35. 420%

36. 347%

ANS:- Option B (320%)

Q10. **Direction**: Study the following table and answer the questions given below it.

The following table gives information about the current market price, high and low price of 52 weeks and the dividend percentage for the selected companies.

WhatsApp/Telegram +91-7075632061

The Stock Market Data for Selected Companies				
Company	Current Market Price (Rs)	High Last 52 Weeks (Rs)	Low Last 52 Weeks (Rs)	Dividend (%)
SLT	6.90	23.00	6.00	25
SIF	16.00	61.21	15.00	29
WIP	12.50	17.00	10.00	20
INF	18.00	31.29	13.00	20
HFC	10.20	12.80	6.75	10
MAF	22.50	36.00	17.00	25

Question: The absolute difference in the 52-week high and low prices is the lowest for which of the company, given in options?

37. SLT

38. MAF

39. WIP

40. HFC

ANS:- Option D (HFC)

Q11. **Direction**: Study the following table and answer the questions given below it.

The following table gives information about the current market price, high and low price of 52 weeks and the dividend percentage for the selected companies.

The Stock Market Data for Selected Companies				
Company	Current Market Price (Rs)	High Last 52 Weeks (Rs)	Low Last 52 Weeks (Rs)	Dividend (%)
SLT	6.90	23.00	6.00	25
SIF	16.00	61.21	15.00	29
WIP	12.50	17.00	10.00	20
INF	18.00	31.29	13.00	20
HFC	10.20	12.80	6.75	10
MAF	22.50	36.00	17.00	25

Question: How much per cent lower from the 52 week high is the low price for INF (approximately)?

41. 58%

42. 61%

43. 62%

44. 66%

WhatsApp/Telegram +91-7075632061

ANS:- Option C (62%)

Q12. **Direction**: Study the following table and answer the questions given below it.

The following table gives information about the current market price, high and low price of 52 weeks and the dividend percentage for the selected companies.

The Stock Market Data for Selected Companies				
Company	Current Market Price (Rs)	High Last 52 Weeks (Rs)	Low Last 52 Weeks (Rs)	Dividend (%)
SLT	6.90	23.00	6.00	25
SIF	16.00	61.21	15.00	29
WIP	12.50	17.00	10.00	20
INF	18.00	31.29	13.00	20
HFC	10.20	12.80	6.75	10
MAF	22.50	36.00	17.00	25

Question: The ratio of the 52 week high price to the second highest for which of the company given in options?

45. SLT

46. WIP

47. SIF

48. MAF

ANS:- Option A (SLT)

Q13.

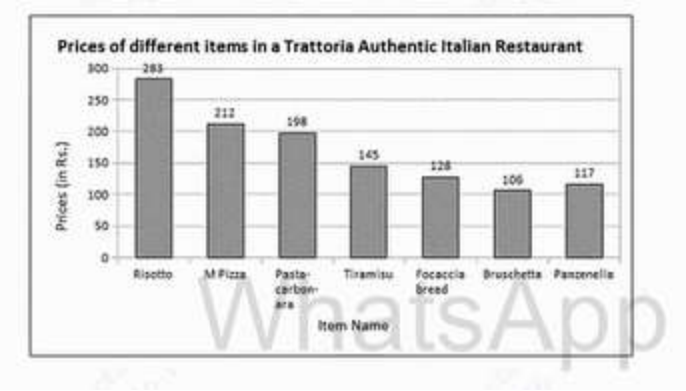

Directions for question: Read the following information and answer the question that follows.

The below graph provides the prices (in Rs.) of different items in Trattoria Authentic Italian Restaurant in Jaipur.

WhatsApp/Telegram +91-7075632061

Question: The price of Risotto is what percentage of price of Bruschetta? (approximately)

49. 275.5%

50. 236.2%

51. 267%

52. 282.4%

ANS:- Option C (267 %)

Q14.

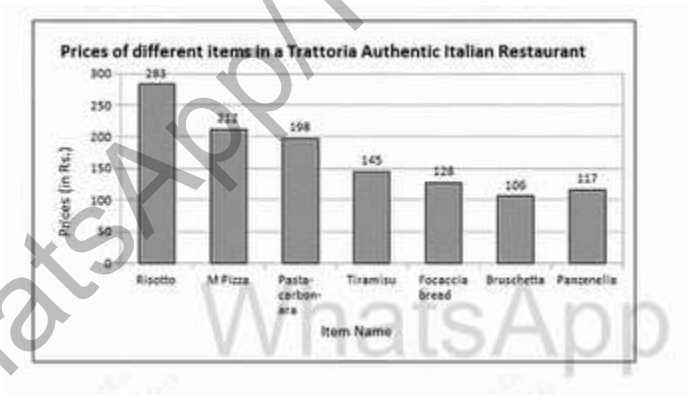

Directions for question: Read the following information and answer the question that follows.

The below graph provides the prices (in Rs.) of different items in Trattoria Authentic Italian Restaurant in Jaipur.

Question: What is the difference in prices of four Focaccia bread and three Triamisu?

53. Rs. 69

WhatsApp/Telegram +91-7075632061

54. Rs. 72

55. Rs. 75

56. Rs. 77

ANS:- Option D (77)

Q15.

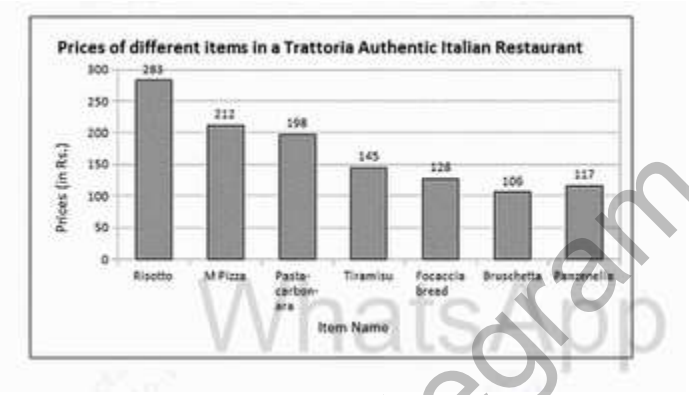

Directions for question: Read the following information and answer the question that follows.

The below graph provides the prices (in Rs.) of different items in Trattoria Authentic Italian Restaurant in Jaipur.

Question: What is the average price of Panzenella. Tiramisu and Pasta carbonara (Approx)?

57. Rs. 149.6

58. Rs. 153.3

59. Rs. 158.6

60. Rs. 163.3

ANS:- Option B (153.3)

Q16. Which of the following will come in place of the question mark (?) in the following sequence so that

WhatsApp/Telegram +91-7075632061

it completes the sequence?

NBD, ODG, PFJ, QHM, (?)

61. RKO

62. RIP

63. RIO

64. RJP

ANS:- Option B (RIP)

Q17. If 'A' is in West of 'B', who is in North of C. "D' is in North-East of 'C' and North of E F is in South-East of C. Then find the direction in which 'A' is located with respect to the 'F'?

65. South-West

66. North

67. North-West

68. West

ANS:- Option D (West)

Q18.

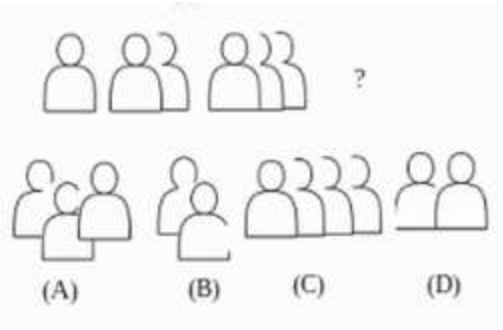

Which comes in the place of question mark?

WhatsApp/Telegram +91-7075632061

69. A

70. B

71. C

72. D

ANS:- Option C

Q19.

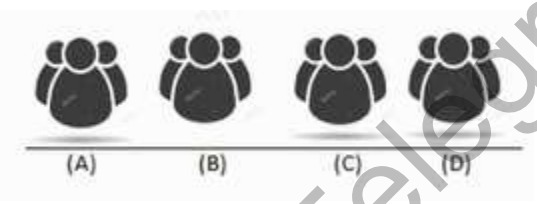

Spot the odd one out.

73. A

74. B

75. C

76. D

ANS:- Option B

Q20.

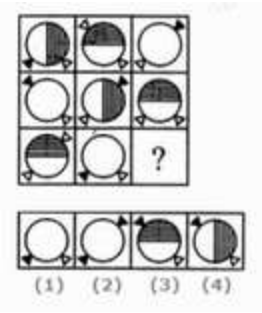

Which figure is next in the series?

WhatsApp/Telegram +91-7075632061

77. (1)

78. (2)

79. (3)

80. (4)

ANS:- Option D (4)

Q21. Answer the questions based on the information given below:

Consider the following six step process

Step (1): Divide by 3

Step (2): If greater than 25 go to Step (4) and continue from there, otherwise proceed to Step (3)

Step (3): Add 5

Step (4): Multiply with 4

Step (5): If less than 100 multiply with 2 otherwise proceed to step (6)

Step (6): Subtract 60

If the input value 84 then what will be final result?

81. 64

82. 56

83. 48

84. 52

WhatsApp/Telegram +91-7075632061

ANS:- Option D (52)

Q22. If **NUMBER** is coded as $*&#8@ and **BELT** is coded as #82% then what is the code for **BUTTER**?

85. #8228@

86. #*%%8@

87. S*%%8@

88. #&%%2@

ANS:- Option C ($*%%8@)

Q23. government schools start appointing only PGTs, then most of the candidates preparing for the TET exam will be disappointed. Such a reduction in the number of candidates will increase the chances for PG candidates.

On which of the following assumptions does the conclusion drawn in the 1st sentence depend?

89. The school authorities will definitely take this decision

90. Lesser number of PG candidates apply for the TET exam.

91. Most candidates taking the TET exam have not done PG,

92. A PG degree is imperative for a teaching career.

ANS:- Option C (Most candidates taking TET exam have not done PG.)

Q24. **Statement**: Old ideas are replaced by new ones

Which of the following can be concluded from the given statement?

WhatsApp/Telegram +91-7075632061

(I) We should discard old ideas because they are old

(II) Change is the law of nature

93. Only II

94. Only I

95. Both I and II

96. Neither I nor II

ANS:- Option A (Only 2)

Q25. Statement: Should the government prohibit imports in India?

Which of the following statement(s), if true, weaken the above statement?

I. It is good for social, health, environment, wildlife and secunty concerns.

II. The government of India wants us to purchase products made in India so that Indian manufacturers make more profit.

III. Free Market Policy is something that benefits everyone.

97. Both I and III

98. Only III

99. Both I and II

100. I, II and III

ANS:- Option B (Only 3)

Q26. Statement: Shiva told the broker that he wanted a two-sharing flat in Bellyband area for immediate possession.

WhatsApp/Telegram +91-7075632061

Which of the assumptions is implicit in the statement?

(1) Flats are available in the Bellyband area.

(II) Shiva will live there at least for a year.

(III) The broker will sell as per Shiva's requirement.

101. II and III both

102. Only I

103. Only III

104. All I, II and III

ANS:- Option C (Only 3)

Q27. Statement: In the essay writing competition, most of the students write in English.

Which of the following options can be concluded from the statement?

105. Some students write in English.

106. Mostly, it is students from English medium schools who appear in this competition.

107. In this competition, no student writes in a language other than English.

108. All the studerits who appear in this competition write essays in English.

ANS:- Option B

Q28. Harry is taller than Garry and Barry is shorter than Garry. Who is the tallest among them?

109. Garry

110. Harry

WhatsApp/Telegram +91-7075632061

111. Barry

112. Cannot be determined

ANS:- Option B (Harry)

Q29. In a five-storied building, where the topmost ficor is numbered as 5, Megha lives on the 3rd floor and Kajal lives two floors below her. Nitin lives just above Jishnu. Which floor does Jishnu live in?

113. 2nd

114. 4th

115. 5th

116. 1st

ANS:- Option A (2nd Floor)

Q30. Among four friends, one of them is Gohar, Anil got more marks than only one friend. And Punit got less marks than only one friend, who is not Hari, then which of the following statement is correct?

117. Punit got the third highest marks among them.

118. Hari got the highest marks

119. Gohar's rank is two positions better than Anil

120. Anil got the second highest marks.

ANS:- Option C (“Gohar's rank is two positions better than Anil.")

WhatsApp/Telegram +91-7075632061

Q31. Choose the option that meaningfully completes the sentence.

_____ sailing towards the land, everyone on the shore became active.

121. While the boat was

122. When a boat be

123. Where boatings

124. Which is the boat

ANS:- Option A (While the boat was sailing)

Q32. Choose the option that meaningfully completes the sentence.

Having graduated from a prestigious law school, she embarked _____ a career in law.

125. In

126. Son

127. at

128. towards

ANS:- Option D (towards)

Q33. Choose the option that meaningfully completes the sentence.

_____ students have written an e-mail.

129. Each

130. Every

131. The

WhatsApp/Telegram +91-7075632061

132. Them

ANS:- Option C (the)

Q34. Out of the four underlined phrases marked (A), (B), (C) and (D), choose the phrase which is wrong or inappropriate in the context of the sentence

If he <u>were not</u> (A) get back <u>on the road</u> (B) soon, <u>he would</u> (C) be late <u>for his appointment</u> (D)

133. A

134. B

135. C

136. D

ANS:- Option A

Q35. Out of the four underlined phrases marked (A), (B), (C) and (D), choose the phrase which is wrong or inappropriate in the context of the sentence.

That <u>whole matter</u> (A) <u>is still</u> (B) <u>a to very much</u> (C) <u>under investigation</u> (D)

137. A

138. B

139. C

140. D

ANS:- Option C

WhatsApp/Telegram +91-7075632061

Q36. Out of the four underlined phrases marked (A), (B), (C) and (D), choose the phrase which is wrong or inappropriate in the context of the sentence.

Do not take things that don't belong to you (A) without permission. This includes office supplies. (B) food of the refrigerator (C) or other items in the (D) office.

141. A

142. B

143. C

144. D

ANS:- Option A

Q37. **Direction**: identify if the underlined part in the below sentence is incorrect. If yes, choose the option which makes the sentence grammatically correct. If no, choose the option that is the same as the underlined part.

They gossiped about many things at lunch, they always have notorious things to say about their colleagues.

145. They gossiped

146. They gossip

147. They will gossip

148. Although they gossip

ANS:- Option C

Q38. **Direction**: identify if the underlined part in the below sentence is incorrect. If yes, choose the option which makes the sentence grammatically correct. If no, choose the option that is the same as the

WhatsApp/Telegram +91-7075632061

underlined part.

I do not <u>believe upon</u> anyone at the first meeting. especially in business.

149. believe upon

150. believe into

151. believe

152. believe in

ANS:- Option C

Q39. Choose the option with the correct punctuation.

153. I can't go out tonight, I'm running a marathon tomorrow

154. I can't go out tonight I'm running a marathon tomorrow.

155. I can't go out tonight, I'm running a marathon tomorrow

156. I can't go out tonight: I'm running a marathon tomorrow.

ANS:- Option C

Q40. Choose the option with the correct punctuation.

157. The mistake, which could have been avoided costed them a fortune.

158. The mistake, which could have been avoided; costed them a fortune.

159. The mistake which could have been avoided, costed them a fortune.

160. The mistake, which could have been avoided, costed them a fortune.

ANS:- Option C

WhatsApp/Telegram +91-7075632061

Q41. Choose the most logical order of the given sentences to construct a coherent paragraph.

A. The stump is about 2 feet in diameter at the waterline and stands approximately 4 feet above the water. Its surface has been bleached white by the elements.

B. Fontinalis, a mass present in the waters of Crater Lake at a depth of 394 feet, also grows on the Old Man of the Lake, the only place the moss is found near the surface.

C. The Old Man of the Lake is a 30-foot tall tree stump, most likely a hemlock, that has been bobbing vertically in Oregon's Crater Lake since at least 1896.

D. The exposed end of the floating tree is splintered and worn but wide and buoyant enough to support a person's weight.

161. CABD

162. BDAC

163. BACD

164. CADB

ANS:- Option A (CABD)

Q42. **Direction**: Out of the words/phrases given below the position of 1 is fixed. Choose the most logical order of the remaining words/phrases to construct a coherent sentence

1 Dolphins are

P. highly social animals often

Q. greatly between species and locations

R. dozen individuals, though

WhatsApp/Telegram +91-7075632061

S. pod sizes and structures vary

T. living in pods of up to a

165. PQRST

166. QRSTP

167. PTRSQ

168. SRTQP

ANS:- Option C (PTRSQ)

Q43. **Direction**: Read the pessage given below and answer the question that follows. There may be more than one questioni(s) based on the below passage

There was once in the country of Alfbay, a sad city, the saddest of cities a city so runiously sad that it had forgotten its name. it stood by a mournful see full of glumfish, which were so miserable to eat that they made people belch with melancholy even though the skies were blue

In the North of sad city stood mighty factories in which (so I'm told) sadness was actually manufactured, packaged and sent all over the works which never seemed to get enough of it. Black sticle poured out of the chimneys of the sadness factives and hung over the city the bad news

And in the depths of the city beyond an old zone of ruined bulidings that locked like broken hearts, there lived a happy young fellow by the name of Haroun, the only child of the story teller Rashid Khalifa, whose cheerfulness was famous throughout that unhappy metropolis, and whose never-ending stream of tall short and sending tales had earned him not one but two nick names. To his admiers he was Rashid the Ocean of Nations, as stuffed with cheery stones as the sea of glumfish, but to his jealous rivals he was the Shah of Blah. To his wide Soraya Rashid was for many years as loving a husband as anyone could with for and during these years Haroun grew up in a home in which, instead misery and frowns, he had his father's ready leughter and his mother's sweet voice raised in song.

Question: What is manufactured in the city?

169. Black smoke

170. Melanocytes

171. Sadness

WhatsApp/Telegram +91-7075632061

172. Cheerfulness

ANS:- Option C(sadness)

Q44. **Direction**: Read the pessage given below and answer the question that follows. There may be more than one questioni(s) based on the below passage

There was once in the country of Alfbay, a sad city, the saddest of cities a city so runiously sad that it had forgotten its name. it stood by a mournful see full of glumfish, which were so miserable to eat that they made people belch with melancholy even though the skies were blue

In the North of sad city stood mighty factories in which (so I'm told) sadness was actually manufactured, packaged and sent all over the works which never seemed to get enough of it. Black sticle poured out of the chimneys of the sadness factives and hung over the city the bad news

And in the depths of the city beyond an old zone of ruined bulidings that locked like broken hearts, there lived a happy young fellow by the name of Haroun, the only child of the story teller Rashid Khalifa, whose cheerfulness was famous throughout that unhappy metropolis, and whose never-ending stream of tall short and sending tales had earned him not one but two nick names. To his admiers he was Rashid the Ocean of Nations, as stuffed with cheery stones as the sea of glumfish, but to his jealous rivals he was the Shah of Blah. To his wide Soraya Rashid was for many years as loving a husband as anyone could with for and during these years Haroun grew up in a home in which, instead misery and frowns, he had his father's ready leughter and his mother's sweet voice raised in song.

Question. Who, inn the story is the Shah of Blah?

173. Soraya

174. Rashid

175. Haroun

176. Alifbay

ANS:- Option C

WhatsApp/Telegram +91-7075632061

Q45. **Direction**: Read the pessage given below and answer the question that follows. There may be more than one questioni(s) based on the below passage

There was once in the country of Alfbay, a sad city, the saddest of cities a city so runiously sad that it had forgotten its name. it stood by a mournful see full of glumfish, which were so miserable to eat that they made people belch with melancholy even though the skies were blue

In the North of sad city stood mighty factories in which (so I'm told) sadness was actually manufactured, packaged and sent all over the works which never seemed to get enough of it. Black sticle poured out of the chimneys of the sadness factives and hung over the city the bad news

And in the depths of the city beyond an old zone of ruined bulidings that locked like broken hearts, there lived a happy young fellow by the name of Haroun, the only child of the story teller Rashid Khalifa, whose cheerfulness was famous throughout that unhappy metropolis, and whose never-ending stream of tall short and sending tales had earned him not one but two nick names. To his admiers he was Rashid the Ocean of Nations, as stuffed with cheery stones as the sea of glumfish, but to his jealous rivals he was the Shah of Blah. To his wide Soraya Rashid was for many years as loving a husband as anyone could with for and during these years Haroun grew up in a home in which, instead misery and frowns, he had his father's ready leughter and his mother's sweet voice raised in song.

Question: What according to the passage are broken hearts?

177. Ruined buildings

178. City of Alifbay

179. People of the sad city

180. The family members of Haroun

ANS:- Option A (ruined buildings)

Q1. Two pipes can together fill a tank in 4 hours. One of them alone takes 10 hours to fill the tank. Find the time taken by the other pipe to fill the tank, if it's working alone

1. 3/10 hours
2. 3/20 hours
3. 10/3 hours
4. 20/3 hours

WhatsApp/Telegram +91-7075632061

ANS:- Option D (20/3 hours)

Q2. Four bells toll at intervals of 10, 15, 20 and 30 sec respectively. If they toll together at 10:32 am. then at what time between 11:20 am and 11:25 am. will they toll together again?

5. 11:21 a.m
6. 11:22 a.m
7. 11:23 a.m
8. All of the given options

ANS:- Option A (11:21 am)

Q3. What is the smallest number which has exactly 8 factors?

9. 16
10. 24
11. 30
12. 64

ANS:- Option C (30)

Q4. If Ms. Pobtained a score of 492 out of 600 in a game, calculate her percentage of score in that game?

13. 86%

WhatsApp/Telegram +91-7075632061

14. 89%

15. 82%

16. 94%

ANS:- Option C (82%)

Q5. What is value of 10% of 20% of 30% of 1257

17. 1/2

18. 1/4

19. 3/4

20. 2/3

ANS:- Option C (3/4)

Q6. If P is riding his bike at the speed of 60 kmph, then in how many hours will he cover a distance of 540 km?

21. 9 hours

22. 8 hours

23. 10 hours

24. 12 hours

ANS:- Option A (9 hours)

WhatsApp/Telegram +91-7075632061

Q7. Sushmita bought a painting for Rs 10,598. She sold it for Rs. 9.487. What is the amount she lost on that painting?

25. Rs. 1,111

26. Rs. 1,121

27. Rs. 991

28. Rs. 1,100

ANS:- Option A (1,111)

Q8.

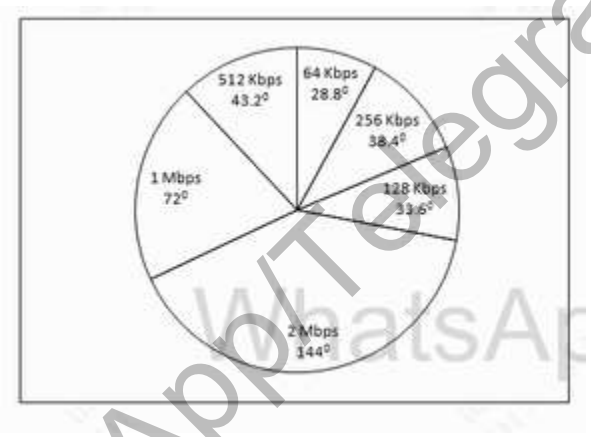

Direction: The question is based on the pie chart given below

Share of Revenue obtained from each type (by capacity) of connection sold by VSNL out of total revenue of VSNL from sales of connections (for the year 2001).

Total Revenue from sale of connections by VSNL in 2001 = Rs. 15 lakh

Total number of connections = 10000

Question: If VSNL's revenue from sales of 1 Mbps-connections in 2000 was Rs. 220,000, then what is the percentage increase in the same from 2000 to 2001

29. 36.36%

30. 33,33%

WhatsApp/Telegram +91-7075632061

31. 28.56%

32. 23.21

ANS:- Option A (36.36%)

Q9.

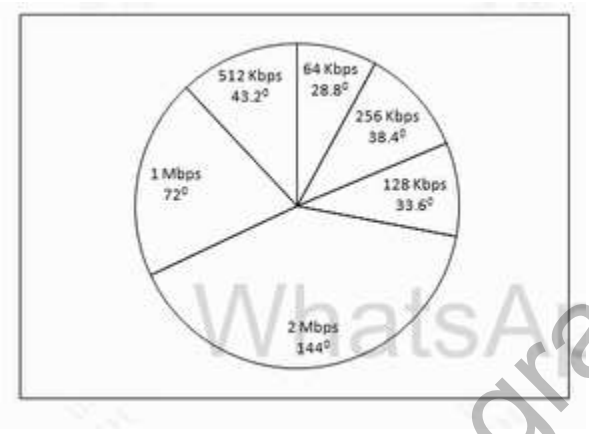

Direction: The question is based on the pie chart given below

Share of Revenue obtained from each type (by capacity) of connection sold by VSNL out of total revenue of VSNL from sales of connections (for the year 2001).

Total Revenue from sale of connections by VSNL in 2001 = Rs. 15 lakh

Total number of connections = 10000

Question:VSNL's revenue from 2 Mbps connection is what percentage of the revenue from 512 Kbps connections in 2000 given that the revenue from 2 Mbps connections has increased by 25% and that of 512 Kbps by 20% from 2000 to 2001?

33. 220%

34. 320%

35. 420%

36. 347%

ANS:- Option B (320%)

WhatsApp/Telegram +91-7075632061

Q10. **Direction**: Study the following table and answer the questions given below it.

The following table gives information about the current market price, high and low price of 52 weeks and the dividend percentage for the selected companies.

The Stock Market Data for Selected Companies				
Company	Current Market Price (Rs)	High Last 52 Weeks (Rs)	Low Last 52 Weeks (Rs)	Dividend (%)
SLT	6.90	23.00	6.00	25
SIF	16.00	61.21	15.00	29
WIP	12.50	17.00	10.00	20
INF	18.00	31.29	13.00	20
HFC	10.20	12.80	6.75	10
MAF	22.50	36.00	17.00	25

Question: The absolute difference in the 52-week high and low prices is the lowest for which of the company, given in options?

37. SLT

38. MAF

39. WIP

40. HFC

ANS:- Option D (HFC)

Q11. **Direction**: Study the following table and answer the questions given below it.

The following table gives information about the current market price, high and low price of 52 weeks and the dividend percentage for the selected companies.

The Stock Market Data for Selected Companies				
Company	Current Market Price (Rs)	High Last 52 Weeks (Rs)	Low Last 52 Weeks (Rs)	Dividend (%)
SLT	6.90	23.00	6.00	25
SIF	16.00	61.21	15.00	29
WIP	12.50	17.00	10.00	20
INF	18.00	31.29	13.00	20
HFC	10.20	12.80	6.75	10
MAF	22.50	36.00	17.00	25

WhatsApp/Telegram +91-7075632061

Question: How much per cent lower from the 52 week high is the low price for INF (approximately)?

41. 58%

42. 61%

43. 62%

44. 66%

ANS:- Option C (62%)

Q12. **Direction**: Study the following table and answer the questions given below it.

The following table gives information about the current market price, high and low price of 52 weeks and the dividend percentage for the selected companies.

The Stock Market Data for Selected Companies				
Company	Current Market Price (Rs)	High Last 52 Weeks (Rs)	Low Last 52 Weeks (Rs)	Dividend (%)
SLT	6.90	23.00	6.00	25
SIF	16.00	61.21	15.00	29
WIP	12.50	17.00	10.00	20
INF	18.00	31.29	13.00	20
HFC	10.20	12.80	6.75	10
MAF	22.50	36.00	17.00	25

Question: The ratio of the 52 week high price to the second highest for which of the company given in options?

45. SLT

46. WIP

47. SIF

48. MAF

ANS:- Option A (SLT)

Q13.

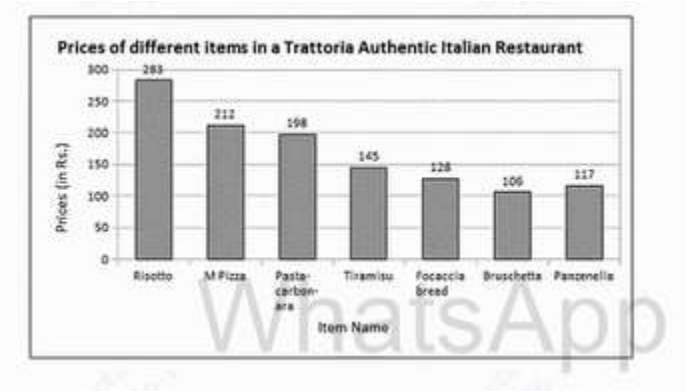

Directions for question: Read the following information and answer the question that follows.

WhatsApp/Telegram +91-7075632061

The below graph provides the prices (in Rs.) of different items in Trattoria Authentic Italian Restaurant in Jaipur.

Question: The price of Risotto is what percentage of price of Bruschetta? (approximately)

49. 275.5%

50. 236.2%

51. 267%

52. 282.4%

ANS:- Option C (267 %)

Q14.

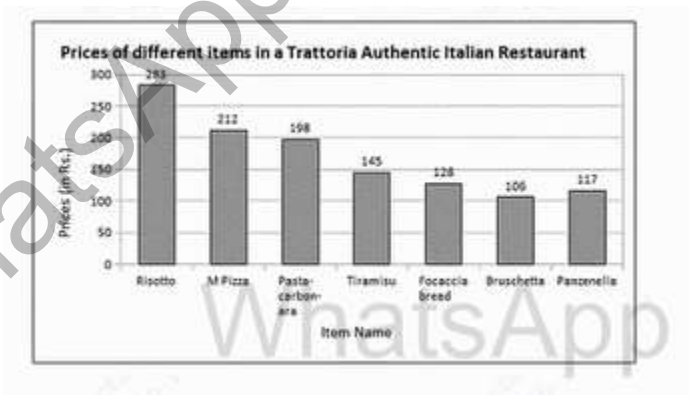

Directions for question: Read the following information and answer the question that follows.

The below graph provides the prices (in Rs.) of different items in Trattoria Authentic Italian Restaurant in Jaipur.

Question: What is the difference in prices of four Focaccia bread and three Triamisu?

WhatsApp/Telegram +91-7075632061

53. Rs. 69

54. Rs. 72

55. Rs. 75

56. Rs. 77

ANS:- Option D (77)

Q15.

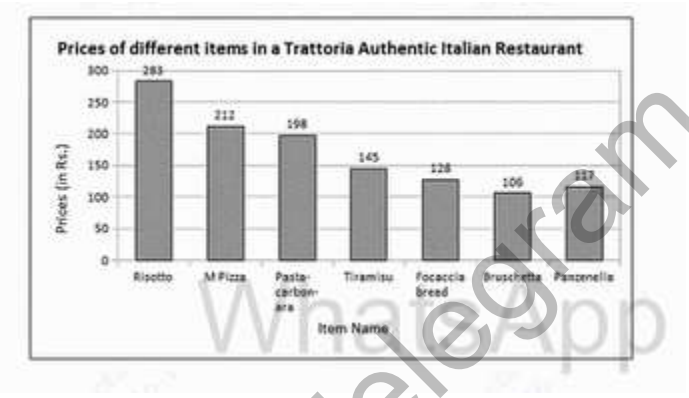

Directions for question: Read the following information and answer the question that follows.

The below graph provides the prices (in Rs.) of different items in Trattoria Authentic Italian Restaurant in Jaipur.

Question: What is the average price of Panzenella. Tiramisu and Pasta carbonara (Approx)?

57. Rs. 149.6

58. Rs. 153.3

59. Rs. 158.6

60. Rs. 163.3

ANS:- Option B (153.3)

WhatsApp/Telegram +91-7075632061

Q16. Which of the following will come in place of the question mark (?) in the following sequence so that it completes the sequence?

NBD, ODG, PFJ, QHM, (?)

61. RKO

62. RIP

63. RIO

64. RJP

ANS:- Option B (RIP)

Q17. If 'A' is in West of 'B', who is in North of C. "D' is in North-East of 'C' and North of E F is in South-East of C. Then find the direction in which 'A' is located with respect to the 'F'?

65. South-West

66. North

67. North-West

68. West

ANS:- Option D (West)

Q18.

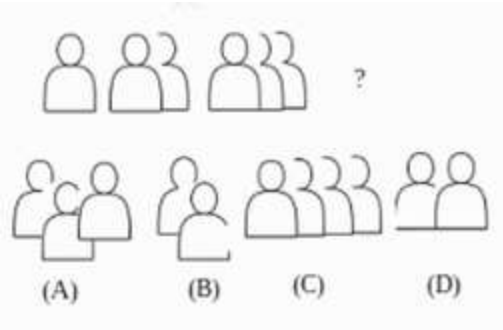

Which comes in the place of question mark?

WhatsApp/Telegram +91-7075632061

69. A

70. B

71. C

72. D

ANS:- Option C

Q19.

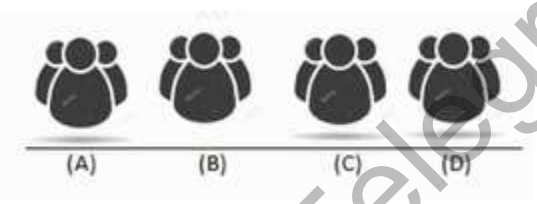

Spot the odd one out.

73. A

74. B

75. C

76. D

ANS:- Option B

Q20.

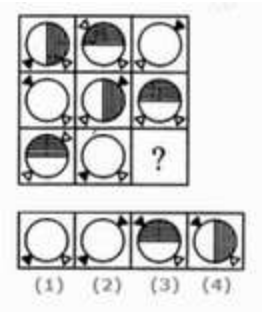

Which figure is next in the series?

WhatsApp/Telegram +91-7075632061

77. (1)

78. (2)

79. (3)

80. (4)

ANS:- Option D (4)

Q21. Answer the questions based on the information given below:

Consider the following six step process

Step (1): Divide by 3

Step (2): If greater than 25 go to Step (4) and continue from there, otherwise proceed to Step (3)

Step (3): Add 5

Step (4): Multiply with 4

Step (5): If less than 100 multiply with 2 otherwise proceed to step (6)

Step (6): Subtract 60

If the input value 84 then what will be final result?

81. 64

82. 56

83. 48

84. 52

WhatsApp/Telegram +91-7075632061

ANS:- Option D (52)

Q22. If **NUMBER** is coded as $*&#8@ and **BELT** is coded as #82% then what is the code for **BUTTER**?

85. #8228@

86. #*%%8@

87. S*%%8@

88. #&%%2@

ANS:- Option C ($*%%8@)

Q23. government schools start appointing only PGTs, then most of the candidates preparing for the TET exam will be disappointed. Such a reduction in the number of candidates will increase the chances for PG candidates.

On which of the following assumptions does the conclusion drawn in the 1st sentence depend?

89. The school authorities will definitely take this decision

90. Lesser number of PG candidates apply for the TET exam.

91. Most candidates taking the TET exam have not done PG,

92. A PG degree is imperative for a teaching career.

ANS:- Option C (Most candidates taking TET exam have not done PG.)

Q24. **Statement**: Old ideas are replaced by new ones

Which of the following can be concluded from the given statement?

WhatsApp/Telegram +91-7075632061

(I) We should discard old ideas because they are old

(II) Change is the law of nature

93. Only II

94. Only I

95. Both I and II

96. Neither I nor II

ANS:- Option A (Only 2)

Q25. Statement: Should the government prohibit imports in India?

Which of the following statement(s), if true, weaken the above statement?

I. It is good for social, health, environment, wildlife and secunty concerns.

II. The government of India wants us to purchase products made in India so that Indian manufacturers make more profit.

III. Free Market Policy is something that benefits everyone.

97. Both I and III

98. Only III

99. Both I and II

100. I, II and III

ANS:- Option B (Only 3)

Q26. Statement: Shiva told the broker that he wanted a two-sharing flat in Bellyband area for immediate possession.

WhatsApp/Telegram +91-7075632061

Which of the assumptions is implicit in the statement?

(1) Flats are available in the Bellyband area.

(II) Shiva will live there at least for a year.

(III) The broker will sell as per Shiva's requirement.

101. II and III both

102. Only I

103. Only III

104. All I, II and III

ANS:- Option C (Only 3)

Q27. Statement: In the essay writing competition, most of the students write in English.

Which of the following options can be concluded from the statement?

105. Some students write in English.

106. Mostly, it is students from English medium schools who appear in this competition.

107. In this competition, no student writes in a language other than English.

108. All the studerits who appear in this competition write essays in English.

ANS:- Option B

Q28. Harry is taller than Garry and Barry is shorter than Garry. Who is the tallest among them?

109. Garry

110. Harry

WhatsApp/Telegram +91-7075632061

111. Barry

112. Cannot be determined

ANS:- Option B (Harry)

Q29. In a five-storied building, where the topmost ficor is numbered as 5, Megha lives on the 3rd floor and Kajal lives two floors below her. Nitin lives just above Jishnu. Which floor does Jishnu live in?

113. 2nd

114. 4th

115. 5th

116. 1st

ANS:- Option A (2nd Floor)

Q30. Among four friends, one of them is Gohar, Anil got more marks than only one friend. And Punit got less marks than only one friend, who is not Hari, then which of the following statement is correct?

117. Punit got the third highest marks among them.

118. Hari got the highest marks

119. Gohar's rank is two positions better than Anil

120. Anil got the second highest marks.

ANS:- Option C (“Gohar's rank is two positions better than Anil.")

WhatsApp/Telegram +91-7075632061

Q31. Choose the option that meaningfully completes the sentence.

_____ sailing towards the land, everyone on the shore became active.

121. While the boat was

122. When a boat be

123. Where boatings

124. Which is the boat

ANS:- Option A (While the boat was sailing)

Q32. Choose the option that meaningfully completes the sentence.

Having graduated from a prestigious law school, she embarked _____ a career in law.

125. In

126. Son

127. at

128. towards

ANS:- Option D (towards)

Q33. Choose the option that meaningfully completes the sentence.

_____ students have written an e-mail.

129. Each

130. Every

131. The

WhatsApp/Telegram +91-7075632061

132. Them

ANS:- Option C (the)

Q34. Out of the four underlined phrases marked (A), (B), (C) and (D), choose the phrase which is wrong or inappropriate in the context of the sentence

If he <u>were not</u> (A) get back <u>on the road</u> (B) soon, <u>he would</u> (C) be late <u>for his appointment</u> (D)

133. A

134. B

135. C

136. D

ANS:- Option A

Q35. Out of the four underlined phrases marked (A), (B), (C) and (D), choose the phrase which is wrong or inappropriate in the context of the sentence.

That <u>whole matter</u> (A) <u>is still</u> (B) <u>a to very much</u> (C) <u>under investigation</u> (D)

137. A

138. B

139. C

140. D

ANS:- Option C

WhatsApp/Telegram +91-7075632061

Q36. Out of the four underlined phrases marked (A), (B), (C) and (D), choose the phrase which is wrong or inappropriate in the context of the sentence.

Do not take things that don't belong to you (A) without permission. This includes office supplies. (B) food of the refrigerator (C) or other items in the (D) office.

141. A

142. B

143. C

144. D

ANS:- Option A

Q37. **Direction**: identify if the underlined part in the below sentence is incorrect. If yes, choose the option which makes the sentence grammatically correct. If no, choose the option that is the same as the underlined part.

They gossiped about many things at lunch, they always have notorious things to say about their colleagues.

145. They gossiped

146. They gossip

147. They will gossip

148. Although they gossip

ANS:- Option C

Q38. **Direction**: identify if the underlined part in the below sentence is incorrect. If yes, choose the option which makes the sentence grammatically correct. If no, choose the option that is the same as the

WhatsApp/Telegram +91-7075632061

underlined part.

I do not <u>believe upon</u> anyone at the first meeting. especially in business.

149. believe upon

150. believe into

151. believe

152. believe in

ANS:- Option C

Q39. Choose the option with the correct punctuation.

153. I can't go out tonight, I'm running a marathon tomorrow

154. I can't go out tonight I'm running a marathon tomorrow.

155. I can't go out tonight, I'm running a marathon tomorrow

156. I can't go out tonight: I'm running a marathon tomorrow.

ANS:- Option C

Q40. Choose the option with the correct punctuation.

157. The mistake, which could have been avoided costed them a fortune.

158. The mistake, which could have been avoided; costed them a fortune.

159. The mistake which could have been avoided, costed them a fortune.

160. The mistake, which could have been avoided, costed them a fortune.

ANS:- Option C

WhatsApp/Telegram +91-7075632061

Q41. Choose the most logical order of the given sentences to construct a coherent paragraph.

A. The stump is about 2 feet in diameter at the waterline and stands approximately 4 feet above the water. Its surface has been bleached white by the elements.

B. Fontinalis, a mass present in the waters of Crater Lake at a depth of 394 feet, also grows on the Old Man of the Lake, the only place the moss is found near the surface.

C. The Old Man of the Lake is a 30-foot tall tree stump, most likely a hemlock, that has been bobbing vertically in Oregon's Crater Lake since at least 1896.

D. The exposed end of the floating tree is splintered and worn but wide and buoyant enough to support a person's weight.

161. CABD

162. BDAC

163. BACD

164. CADB

ANS:- Option A (CABD)

Q42. **Direction**: Out of the words/phrases given below the position of 1 is fixed. Choose the most logical order of the remaining words/phrases to construct a coherent sentence

1 Dolphins are

P. highly social animals often

Q. greatly between species and locations

R. dozen individuals, though

WhatsApp/Telegram +91-7075632061

S. pod sizes and structures vary

T. living in pods of up to a

165. PQRST

166. QRSTP

167. PTRSQ

168. SRTQP

ANS:- Option C (PTRSQ)

Q43. **Direction**: Read the pessage given below and answer the question that follows. There may be more than one questioni(s) based on the below passage

There was once in the country of Alfbay, a sad city, the saddest of cities a city so runiously sad that it had forgotten its name. it stood by a mournful see full of glumfish, which were so miserable to eat that they made people belch with melancholy even though the skies were blue

In the North of sad city stood mighty factories in which (so I'm told) sadness was actually manufactured, packaged and sent all over the works which never seemed to get enough of it. Black sticle poured out of the chimneys of the sadness factives and hung over the city the bad news

And in the depths of the city beyond an old zone of ruined bulidings that locked like broken hearts, there lived a happy young fellow by the name of Haroun, the only child of the story teller Rashid Khalifa, whose cheerfulness was famous throughout that unhappy metropolis, and whose never-ending stream of tall short and sending tales had earned him not one but two nick names. To his admiers he was Rashid the Ocean of Nations, as stuffed with cheery stones as the sea of glumfish, but to his jealous rivals he was the Shah of Blah. To his wide Soraya Rashid was for many years as loving a husband as anyone could with for and during these years Haroun grew up in a home in which, instead misery and frowns, he had his father's ready leughter and his mother's sweet voice raised in song.

Question: What is manufactured in the city?

169. Black smoke

170. Melanocytes

171. Sadness

WhatsApp/Telegram +91-7075632061

172. Cheerfulness

ANS:- Option C(sadness)

Q44. **Direction**: Read the pessage given below and answer the question that follows. There may be more than one questioni(s) based on the below passage

There was once in the country of Alfbay, a sad city, the saddest of cities a city so runiously sad that it had forgotten its name. it stood by a mournful see full of glumfish, which were so miserable to eat that they made people belch with melancholy even though the skies were blue

In the North of sad city stood mighty factories in which (so I'm told) sadness was actually manufactured, packaged and sent all over the works which never seemed to get enough of it. Black sticle poured out of the chimneys of the sadness factives and hung over the city the bad news

And in the depths of the city beyond an old zone of ruined bulidings that locked like broken hearts, there lived a happy young fellow by the name of Haroun, the only child of the story teller Rashid Khalifa, whose cheerfulness was famous throughout that unhappy metropolis, and whose never-ending stream of tall short and sending tales had earned him not one but two nick names. To his admiers he was Rashid the Ocean of Nations, as stuffed with cheery stones as the sea of glumfish, but to his jealous rivals he was the Shah of Blah. To his wide Soraya Rashid was for many years as loving a husband as anyone could with for and during these years Haroun grew up in a home in which, instead misery and frowns, he had his father's ready leughter and his mother's sweet voice raised in song.

Question. Who, inn the story is the Shah of Blah?

173. Soraya

174. Rashid

175. Haroun

176. Alifbay

ANS:- Option C

WhatsApp/Telegram +91-7075632061

Q45. **Direction**: Read the pessage given below and answer the question that follows. There may be more than one questioni(s) based on the below passage

There was once in the country of Alfbay, a sad city, the saddest of cities a city so runiously sad that it had forgotten its name. it stood by a mournful see full of glumfish, which were so miserable to eat that they made people belch with melancholy even though the skies were blue

In the North of sad city stood mighty factories in which (so I'm told) sadness was actually manufactured, packaged and sent all over the works which never seemed to get enough of it. Black sticle poured out of the chimneys of the sadness factives and hung over the city the bad news

And in the depths of the city beyond an old zone of ruined bulidings that locked like broken hearts, there lived a happy young fellow by the name of Haroun, the only child of the story teller Rashid Khalifa, whose cheerfulness was famous throughout that unhappy metropolis, and whose never-ending stream of tall short and sending tales had earned him not one but two nick names. To his admiers he was Rashid the Ocean of Nations, as stuffed with cheery stones as the sea of glumfish, but to his jealous rivals he was the Shah of Blah. To his wide Soraya Rashid was for many years as loving a husband as anyone could with for and during these years Haroun grew up in a home in which, instead misery and frowns, he had his father's ready leughter and his mother's sweet voice raised in song.

Question: What according to the passage are broken hearts?

177. Ruined buildings

178. City of Alifbay

179. People of the sad city

180. The family members of Haroun

ANS:- Option A (ruined buildings)

Q1. Four bells toll at intervals of 10, 15, 20 and 30 sec respectively. If they toll together at 10: 32 am then at what time between 11:20 am and 11:25 am will they toll together again?

a. 11:21 am
b. 11:22 a.m
c. 11:23 am
d. All of the given options

ANS:- Option A

WhatsApp/Telegram +91-7075632061

Q2. What is the smallest number which has exactly 8 factors?

a. 16
b. 24
c. 30
d. 64

ANS:- Option C (30)

Q3. The number A is 25% more than B. Find the ratio of A to (A+B)

a. 4:3
b. 3:2
c. 5:9
d. 5:7

ANS:- Option C (5:9)

Q4. If an object travels at 5 feet per sec, how many feet does it travel in one hour?

a. 300
b. 720
c. 1800
d. 18000

ANS:- Option D (18000)

Q5. What is value of 10% of 20% of 30% of 1257

a. 1/2
b. 1/4
c. 3/4
d. 2/3

ANS:- Option c (3/4)

Q6. Sushmita bought a painting for Rs. 10.598. She sold it for Rs 9.487. What is the amount she lost on that painting?

a. Rs. 1,111
b. Rs. 1,121
c. Rs. 991
d. Rs. 1,100

Option A (1111)

WhatsApp/Telegram +91-7075632061

Q7. An apple costs 16 cents and a peach costs 36 cents. The ratio of the cost of a peach to the cost of an apple is

a. 9 : 5
b. 4 : 9
c. 9 : 14
d. 9 : 4

ANS:- Option D (9:4)

Q8.

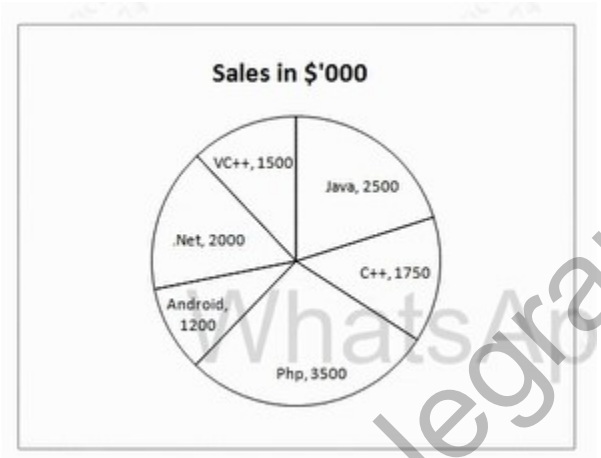

Direction: Answer the question based on the information given below.
XYZ Pvt Ltd a software company working on different domain of technology Sales of XYZ from each domain are increasing by 10% every year Following pre-chart gives domain wise details of sales in 2009-2010.

Question: What is the ratio of sales value of Android in 2010-2011 to Net in 2011-2012?

a. 3:5
b. 7:12
c. 5:9
d. 6:11

ANS:- Option C (5:9)

Q9.

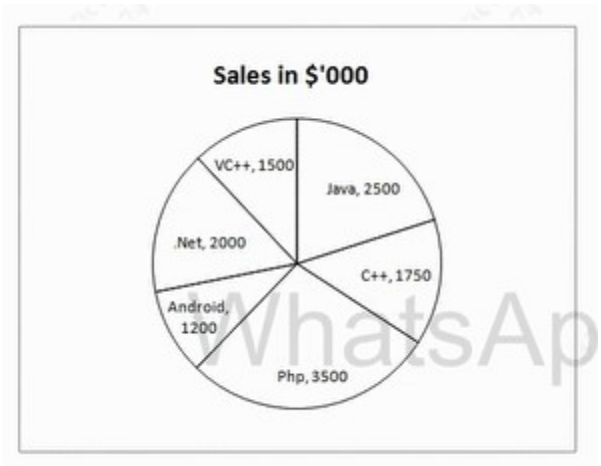

Direction: Answer the question based on the information given below.
XYZ Pvt Ltd a software company working on different domain of technology Sales of XYZ from each domain are increasing by 10% every year Following pre-chart gives domain wise details of sales in 2009-2010.

WhatsApp/Telegram +91-7075632061

Question: What is the difference between the sales Java in 2010-2011 and sales of Net in 2011-2012 (in $ 000)?

a. 330
b. 280
c. 550
d. 605

ANS:- Option A (330)

Q10. **Direction**: Study the following table and answer the questions given below it.
The following table gives information about the current market price, high and low price of 52 weeks and the dividend percentage for the selected companies.

The Stock Market Data for Selected Companies

Company	Current Market Price (Rs)	High Last 52 Weeks (Rs)	Low Last 52 Weeks (Rs)	Dividend (%)
SLT	6.90	23.00	6.00	25
SIF	16.00	61.21	15.00	29
WIP	12.50	17.00	10.00	20
INF	18.00	31.29	13.00	20
HFC	10.20	12.80	6.75	10
MAF	22.50	36.00	17.00	25

Question: The absolute difference in the 52-week high and low prices is the lowest for which of the company given in options?

a. SLT
b. MAF
c. WIP
d. HFC

ANS:- Option D (HFC)

Q11. **Direction**: Study the following table and answer the questions given below it.
The following table gives information about the current market price, high and low price of 52

WhatsApp/Telegram +91-7075632061

weeks and the dividend percentage for the selected companies.

The Stock Market Data for Selected Companies				
Company	Current Market Price (Rs)	High Last 52 Weeks (Rs)	Low Last 52 Weeks (Rs)	Dividend (%)
SLT	6.90	23.00	6.00	25
SIF	16.00	61.21	15.00	29
WIP	12.50	17.00	10.00	20
INF	18.00	31.29	13.00	20
HFC	10.20	12.80	6.75	10
MAF	22.50	36.00	17.00	25

Question: How much per cent lower from the 52 week high is the low price for INF (approximately)?

a. 58%
b. 61%
c. 62%
d. 66%

ANS:- Option C (62%)

Q12. **Direction**: Study the following table and answer the questions given below it.
The following table gives information about the current market price, high and low price of 52 weeks and the dividend percentage for the selected companies.

The Stock Market Data for Selected Companies				
Company	Current Market Price (Rs)	High Last 52 Weeks (Rs)	Low Last 52 Weeks (Rs)	Dividend (%)
SLT	6.90	23.00	6.00	25
SIF	16.00	61.21	15.00	29
WIP	12.50	17.00	10.00	20
INF	18.00	31.29	13.00	20
HFC	10.20	12.80	6.75	10
MAF	22.50	36.00	17.00	25

Question: The ratio of the 52 week high price to the current price is the second highest for which of the company given in options?

a. SLT
b. WIP
c. SIF
d. MAF

ANS:- Option A (SLT)

Q13.

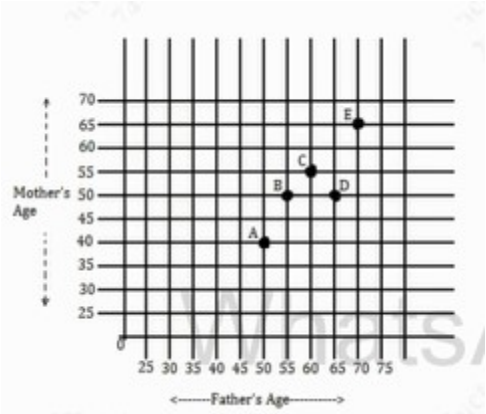

Direction: Read the following information and answer the question that follows.
The diagram below represents the parents age (in years) of 5 students.

WhatsApp/Telegram +91-7075632061

Question: What is the sum total when ages of all the Fathers are put together?

a. 300
b. 260
c. 560
d. 240

ANS:- Option A (300)

Q14.

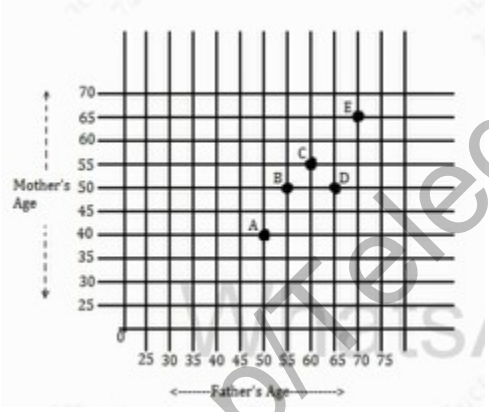

Direction: Read the following information and answer the question that follows.
The diagram below represents the parents age (in years) of 5 students.

Question: What is the average age of all Mothers?

a. 44
b. 52
c. 58
d. 62

ANS:- Option B (52)

Q15.

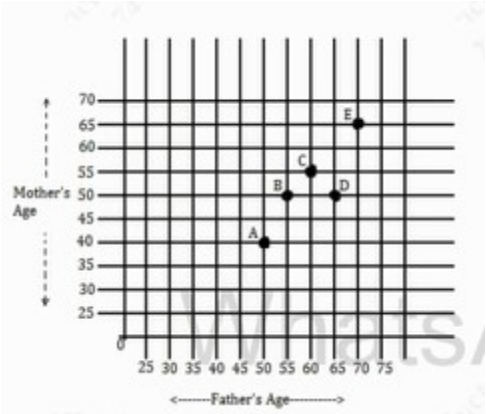

Direction: Read the following information and answer the question that follows.
The diagram below represents the parents age (in years) of 5 students.

WhatsApp/Telegram +91-7075632061

Question: What is the age difference, in years, between the eldest father and the youngest mother?

a. 25
b. 35
c. 30
d. 45

ANS:- Option C(30)

Q16. Which of the following will come in place of the question mark (?) in the following sequence so that it completes the sequence?

NBD, ODG, PFJ, QHM, (?)

a. RKO
b. RIP
c. RIQ
d. RJP

ANS:- Option B (RIP)

Q17. If 'A' is in West of "B', who is in North of 'C'. 'D' is in North-East of 'C' and North of 'E', 'F' is in South-East of 'C'. Then find the direction in which 'A' is located with respect to the 'F'?

a. South-West
b. North
c. North-West
d. West

ANS:- Option D (west)

Q18.

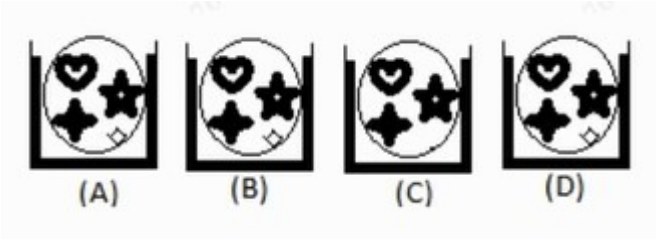

Spot the odd one out?

WhatsApp/Telegram +91-7075632061

a. A
b. B
c. C
d. D

ANS:- Option C

Q19.

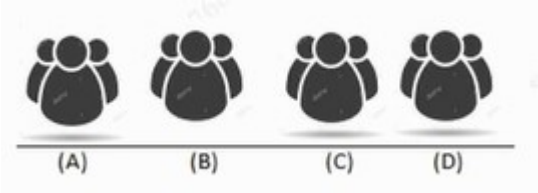

Spot the odd one out?

a. A
b. B
c. C
d. D

ANS:- Option B

Q19.

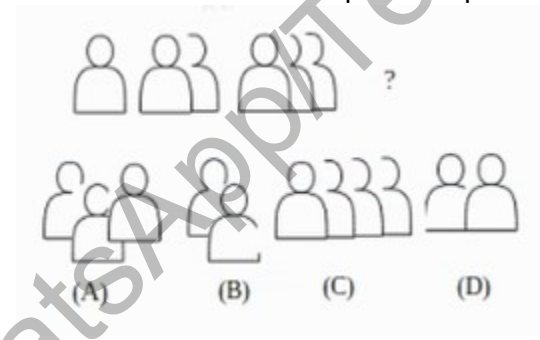

Which comes in the place of question mark?

a. A
b. B
c. C
d. D

ANS:- Option C

WhatsApp/Telegram +91-7075632061

Q21. Answer the questions based on the information given below.

Consider the following six step process.
Step (1) Divide by 3
Step (2) If greater than 25, go to Step (4) and continue from there, otherwise proceed to Step (3)
Step (3): Add S
Step (4): Multiply with 4
Step (5): If less than 100 multiply with 2 otherwise proceed to step (6)
Step (6): Subtract 60
If the input value 84 then what will be final result?

a. 64
b. 56
c. 48
d. 52

ANS:- Option D (52)

Q22. Answer the questions based on the information given below.

Consider the following six step process:
Step (1) Multiply with 5
Step (2). If less than 70, go to Step (4) and continue from there, otherwise proceed to Step (3)
Step (3): Divide by 2
Step (4): Subtract 15
Step (5): If greater than 50 divide by 3, otherwise proceed to step (6)
Step (6) Add 20
If the input value 16 then what will be final result?

a. 75
b. 35
c. 60
d. 45

ANS:- Option D (45)

Q23. **Statement**: A large number of people in China are diagnosed with the fatal Coronavirus.
Which of the suggested courses of action logically follow(s) for pursuing?
(I) India should intensify measures to check passengers who have recently travelled to China, for the life threatening Coronavirus
(II) Passengers travelling by train should be given training on now to tackle the virus.

a. Only II

WhatsApp/Telegram +91-7075632061

b. Only 1
c. Both I and II
d. Neither I nor II

ANS:- Option B (only 1)

Q24. **Statement**: Should the government prohibit imports in India?
Which of the following statement(s), if true, weaken the above statement?
I. It is good for social, health, environment, wildlife and security concerns.
II. The government of India wants us to purchase products made in India so that indian manufacturers make more profit.
III. Free Market Policy is something that benefits everyone.

a. Both I and III
b. Only III
c. Both I and II
d. I, II and III

ANS:- Option B (only3)

Q25. **Statement:** A year after the fall of Nestle India, it had also changed its marlieting and communications strategy by hiring Pete Blackshaw for the new post of global head of digital and social media. Mr Blackshaw a newcomer to Nestle, was recruited to help provide a fresh perspective
Which of the following statements is/are the assumption(s)?
Nestle aimed to package its communication smartly across platforms.
II. The new team will help to achieve business objectives by developing and executing proactive external and internal communications and engagement programmes.

a. Only II
b. Only I
c. Both I and II
d. Neither I nor II

ANS:- Option C

Q26. **Statement**: Old ideas are replaced by new ones
Which of the following can be concluded from the given statement?
(I) We should discard old ideas because they are old
(II) Change is the law of nature

a. Only II
b. Only I
c. Both I and II

WhatsApp/Telegram +91-7075632061

d. Neither I nor II

ANS:- Option A

Q27. Global Warming is the term used to describe the gradual increase in the average temperature of the Earth's atmosphere and its oceans, a change that is believed to be permanently changing the Earth's climate.
Which of the following statements support(s) the argument strongly?
I. There is a great debate among many people, and sometimes in the news, on whether global warming is real
II. The average temperature of the Earth has risen between 0.4 and 0.8 °C over the past 100 years
III. The rising sea levels are due to the melting of the polar ice caps

a. Only I
b. I and III
c. Only II
d. II and III

ANS:- Option C

Q28. A,P,R,S,X and Z are sitting in a row, not necessarily in that order S and Z are in the centre. A and P are at the ends. R is sitting to the left of A. Who is to the right of P?

a. A
b. X
c. S
d. None of these

ANS:- Option D (none)

Q29. In a five-storied building, where the topmost floor is numbered as 5. Megha lives on the 3rd floor and Kajal lives two floors below her. Nitin lives just above Jishnu, Which floor does Jishnu live in?

a. 2nd
b. 4th
c. 5th
d. 1st

ANS:- Option A (2nd floor)

Q30. Sumal got more marks than Vimal and Kamal got less marks than Vimal. Who got the highest mark among them?

WhatsApp/Telegram +91-7075632061

a. sumal
b. kamal
c. vimal
d. cannot be determined

ANS:- Option A (sumal)

Q31. Choose the option that meaningfully completes the sentence.
_____ sailing towards the land, everyone on the shore became active.

a. While the boat was
b. When a boat be
c. Where boatings
d. Which is the boat

ANS:- Option A

Q32. Choose the option that meaningfully completes the sentence.
_____ students have written an e-mail.

a. Each
b. Every
c. The
d. Them

ANS:- Option C (the)

Q33. Choose the option that meaningfully completes the sentence
Having graduated from a prestigious law school, she embarked_____ a career in law.

a. in
b. on
c. at
d. towards

ANS:- Option D (towards)

Q34. Out of the four underlined phrases marked (A), (B), (C) and (D), choose the phrase which is wrong or inappropriate in the context of the sentence.
<u>As they</u> (A) continued the journey. Mr S <u>was clearly, getting tired</u> (B) but the family <u>having function attend on</u> (C) <u>the next day</u> (D)

a. A
b. B

WhatsApp/Telegram +91-7075632061

c. C
d. D

ANS:- Option C

Q35. Out of the four underlined phrases marked (A), (B) (C) and (D). choose the phrase which is wrong or inappropriate in the context of the sentence
Experts suggest that (A) you should take your car to a (B) service station at least (C) three days before you begining your journey (D)

a. A
b. B
c. C
d. D

ANS:- Option D

Q36. Out of the four underlined phrases marked (A), (B), (C) and (D), choose the phrase which is wrong or inappropriate in the context of the sentence
Do not take things that don't belong to you (A) without permission. This includes office supplies, (B) food of the refrigerator, (C) or other items in the (D) office

a. A
b. B
c. C
d. D

ANS:- Option A

Q37. **Direction**: Identify if the underlined part in the below sentence is incorrect. If yes, choose the option which makes the sentence grammatically correct. If no, choose the option that is the same as the underlined part
They gossiped about many things at lunch, they always have notorious things to say about their colleagues.

a. They gossiped
b. They gossip
c. They will gossip
d. Although they gossip

ANS:- Option C

Q38. **Direction**: Identify if the underlined part in the below sentence is incorrect. If yes, choose

WhatsApp/Telegram +91-7075632061

the aption which makes the sentence grammatically correct. If no, choose the option that is the same as the underlined part.
I do not <u>believe upon</u> anyone at the first meeting, especially in business.

a. believe upon
b. believe into
c. believe
d. believe in

ANS:- Option C

Q39. Choose the option with the correct punctuation.

a. "The engine needs a change of oil the mechanic told me.
b. "The engine need's a change of oil," the mechanic told me.
c. "The engine needs a change of oil, the mechanic told me.
d. "The engine needs a change of oil, the mechanic told me.

ANS:- Option C

Q40. Choose the option with the correct punctuation.

a. The boys however, had a completely different opinion.
b. The boys, however, had a completely different opinion.
c. The boys, however had a completely different opinion.
d. The boys however had a completely different opinion.

ANS:- Option C (PTRSQ)

Q41. Choose the most logical order of the given sentences to construct a coherent paragraph.
A. The stump is about 2 feet in diameter at the waterline and stands approximately 4 feet above the water. Its surface has been bleached white by the elements.
B. Fontinalis, a moss present in the waters of Crater Lake at a depth of 394 feet, also grows on the Old Man of the Lake, the only place the moss is found near the surface.
C. The Old Man of the Lake is a 30-foot tall tree stump, most likely a hemlock, that has been bobbing vertically in Oregon's Crater Lake since at least 1896.
D. The exposed end of the floating tree is splintered and worn but wide and buoyant enough to support a person's weight.

a. CABD
b. BDAC
c. BACD
d. CADB

ANS:- Option A (CABD)

WhatsApp/Telegram +91-7075632061

Q43. **Direction**: Read the passage given below and answer the question(s) that follow(s)
in March 2015 Elizabeth Uviebinene had a brainwave that a less determined 22-year-old might have dismissed as a water-cooler pipe dream. It was ignited by a book by Sheryl Sandberg, 'I'd always devoured self-help books growing up - books like Lean in, "says Uvebirené "These were written by white women and were great but they didn't have the added complexities of how to be a black woman and get ahead it was like we didn't exist in these books. 'Sandberg had one chapter in her follow-up book (Option B) about a black woman's experience and it sparked something in me. A need for a sisterhood - I wanted to bottle it."
The bottling, she thought, would come in the form of a book - a bible no less - to offer black teenagers and women the kind of advice she would have liked to have received growing up to help navigate her way to a bigger, freer life. The problem was that she was a marketing manager and not a writer So the perfect person to write it, she decided, was her best frend, Yomi Adegoke then also 22 and working at Channel 4 "Because Yomi's a journalist, I thought she would write it and I would market it, "says Uviebinene "But she sold the idea back to me to both write it together" So that's what they did. It did not matter that they were both working long hours in highly competitive careers - they wrote every evening and weekend for the next year. Nor that neither had written a book before - they simply googled "how to write book' and set up focus groups with friends to discover the breadth of what they needed to research.
Question: Which of the following is true about Elizabeth and Yomi?

a. Elizabeth and Yomi had written books
b. Elizabeth and Yomi had written some unworthy papers.
c. Elizabeth and Yomi had depended on Google for their earlier works.
d. Elizabeth and Yomi had not written books before.

ANS:- Option D

Q44. **Direction**: Read the passage given below and answer the question(s) that follow(s)
in March 2015 Elizabeth Uviebinene had a brainwave that a less determined 22-year-old might have dismissed as a water-cooler pipe dream. It was ignited by a book by Sheryl Sandberg, 'I'd always devoured self-help books growing up - books like Lean in, "says Uvebirené "These were written by white women and were great but they didn't have the added complexities of how to be a black woman and get ahead it was like we didn't exist in these books. 'Sandberg had one chapter in her follow-up book (Option B) about a black woman's experience and it sparked something in me. A need for a sisterhood - I wanted to bottle it."
The bottling, she thought, would come in the form of a book - a bible no less - to offer black teenagers and women the kind of advice she would have liked to have received growing up to help navigate her way to a bigger, freer life. The problem was that she was a marketing manager and not a writer So the perfect person to write it, she decided, was her best frend, Yomi Adegoke then also 22 and working at Channel 4 "Because Yomi's a journalist, I thought she would write it and I would market it, "says Uviebinene "But she sold the idea back to me to both write it together" So that's what they did. It did not matter that they were both working long

WhatsApp/Telegram +91-7075632061

hours in highly competitive careers - they wrote every evening and weekend for the next year. Nor that neither had written a book before - they simply googled "how to write book' and set up focus groups with friends to discover the breadth of what they needed to research.

Question: Which of the following fileds does Elizebeth consider herself good at?

a. Marketing
b. Writing
c. Googling
d. Setting up focus groups

ANS:- Option A (marketing)

Q45. **Direction**: Read the passage given below and answer the question(s) that follow(s)

in March 2015 Elizabeth Uviebinene had a brainwave that a less determined 22-year-old might have dismissed as a water-cooler pipe dream. It was ignited by a book by Sheryl Sandberg, 'I'd always devoured self-help books growing up - books like Lean in, "says Uvebirené "These were written by white women and were great but they didn't have the added complexities of how to be a black woman and get ahead it was like we didn't exist in these books. 'Sandberg had one chapter in her follow-up book (Option B) about a black woman's experience and it sparked something in me. A need for a sisterhood - I wanted to bottle it."

The bottling, she thought, would come in the form of a book - a bible no less - to offer black teenagers and women the kind of advice she would have liked to have received growing up to help navigate her way to a bigger, freer life. The problem was that she was a marketing manager and not a writer So the perfect person to write it, she decided, was her best frend, Yomi Adegoke then also 22 and working at Channel 4 "Because Yomi's a journalist, I thought she would write it and I would market it, "says Uviebinene "But she sold the idea back to me to both write it together" So that's what they did. It did not matter that they were both working long hours in highly competitive careers - they wrote every evening and weekend for the next year. Nor that neither had written a book before - they simply googled "how to write book' and set up focus groups with friends to discover the breadth of what they needed to research.

Question: In Elizabeth's opinon, Sheryl's self-help books _____.

a. were not comprehensive
b. were comprehensive
c. were not comprehensible
d. are found inspiring by black women

ANS:- Option A

Q1. If the cost price of an article is Rs. 300 and the percent mark up is 20% What is the marked price (in Rs.)?

1. 310

WhatsApp/Telegram +91-7075632061

2. 320
3. 360
4. 335

ANS:- Option C

Q2. If Ms. Pobtained a score of 492 out of 600 in a game, calculate her percentage of score in that game?

5. 86%
6. 89%
7. 82%
8. 94%

ANS:- Option C (82%)

Q3. What is the smallest number which has exactly 8 factors?

9. 16
10. 24
11. 30
12. 64

ANS:- Option B and C

WhatsApp/Telegram +91-7075632061

Q4. If the average height of 6 students is 130 cm. A new student of 116 cm joins, Calculate the new average including the height of the new student.

13. 132 cm.
14. 128 cm
15. 124 cm
16. 126 cm

ANS:- Option B (128 cm)

Q5. Four bells toll at intervals of 10, 15, 20 and 30 sec respectively. If they toll together at 10: 32 a.m. then at what time between 11:20 am. and 11:25 am, will they toll together again?

17. 11:21 am
18. 11:22 am
19. 11:23 am
20. All of the given options

ANS:- Option C

Q6. If an object travels at 5 feet per sec. how many feet does it travel in one hour?

21. 300
22. 720
23. 1800
24. 18000

ANS:- Option D

WhatsApp/Telegram +91-7075632061

Q7. Sushmita bought a painting for Rs. 10,598 She sold it for Rs 9,487. What is the amount she lost on that painting?

25. Rs. 1,111

26. Rs. 1,121

27. Rs. 991

28. Rs. 1,100

ANS:- Option A (1,111)

Q8.

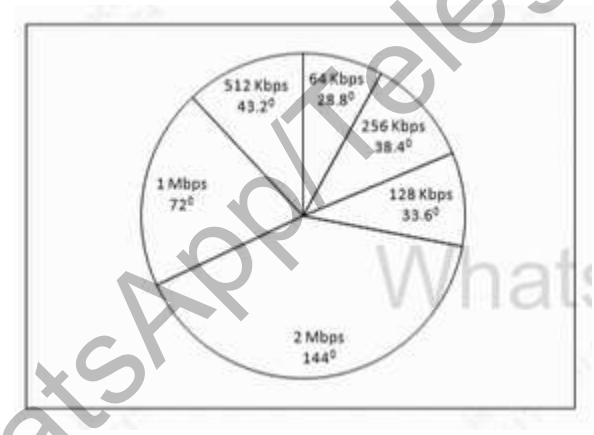

Direction: The question is based on the pie chart given below

Share of Revenue obtained from each type (by capacity) of connection sold by VSNL out of total revenue of VSNL, from sales of connections (for the year 2001).

Total Revenue from sale of connections by VSNL in 2001 - Rs. 15 lakh

Total number of connections 10000

Question: If VSNDs revenue from sales of 1 Mbps-connections in 2000 was Rs. 2,20,000, then what is the percentage increase in the same from 2000 to 20017

WhatsApp/Telegram +91-7075632061

29. 36.36%

30. 33.33%

31. 28.56%

32. 23.21%

ANS:- Option A (36.36%)

Q9.

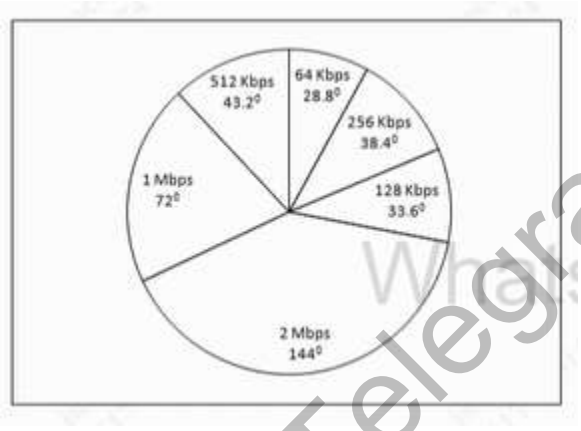

Direction: The question is based on the pie chart given below

Share of Revenue obtained from each type (by capacity) of connection sold by VSNL out of total revenue of VSNL, from sales of connections (for the year 2001).

Total Revenue from sale of connections by VSNL in 2001 - Rs. 15 lakh

Total number of connections 10000

Question: VSNL's revenue from 2 Mbph connection is what percentage of the revenue from 512 kbps connnections in 2000, given that the revenue from 2 mbps connection has increased by 25% and that of 512 kbps by 20% from 2000 to 2001?

33. 220%

34. 320%

35. 420%

36. 347%

WhatsApp/Telegram +91-7075632061

ANS:- Option B (320%)

Q10. Direction: Study the following table and answer the questions given below it

The following table gives information about the current market price, high and low price of 52 weeks and the dividend percentage for the selected companies.

The Stock Market Data for Selected Companies				
Company	Current Market Price (Rs)	High Last 52 Weeks (Rs)	Low Last 52 Weeks (Rs)	Dividend (%)
SLT	6.90	23.00	6.00	25
SIF	16.00	61.21	15.00	29
WIP	12.50	17.00	10.00	20
INF	18.00	31.29	13.00	20
HFC	10.20	12.80	6.75	10
MAF	22.50	36.00	17.00	25

Question: The absolute difference in the 52-week high and low prices is the lowest for which of the company given in option?

37. SLT

38. MAF

39. WIP

40. HFC

ANS:- Option D (HFC)

Q11. **Direction**: Study the following table and answer the questions given below it

The following table gives information about the current market price, high and low price of 52 weeks and the dividend percentage for the selected companies.

The Stock Market Data for Selected Companies				
Company	Current Market Price (Rs)	High Last 52 Weeks (Rs)	Low Last 52 Weeks (Rs)	Dividend (%)
SLT	6.90	23.00	6.00	25
SIF	16.00	61.21	15.00	29
WIP	12.50	17.00	10.00	20
INF	18.00	31.29	13.00	20
HFC	10.20	12.80	6.75	10
MAF	22.50	36.00	17.00	25

Question: How much per cent lower from the 52 week high is the low price for INF (approximately)?

WhatsApp/Telegram +91-7075632061

41. 58%

42. 61%

43. 62%

44. 66%

ANS:- Option C (62%)

Q12. **Direction**: Study the following table and answer the questions given below it

The following table gives information about the current market price, high and low price of 52 weeks and the dividend percentage for the selected companies.

The Stock Market Data for Selected Companies				
Company	Current Market Price (Rs)	High Last 52 Weeks (Rs)	Low Last 52 Weeks (Rs)	Dividend (%)
SLT	6.90	23.00	6.00	25
SIF	16.00	61.21	15.00	29
WIP	12.50	17.00	10.00	20
INF	18.00	31.29	13.00	20
HFC	10.20	12.80	6.75	10
MAF	22.50	36.00	17.00	25

Question: The ratio of the 52 week high price to the current price is second highest for the company given in options?

45. SLT

46. WIP

47. SIF

48. MAF

ANS:- Option A (SLT)

Q13.

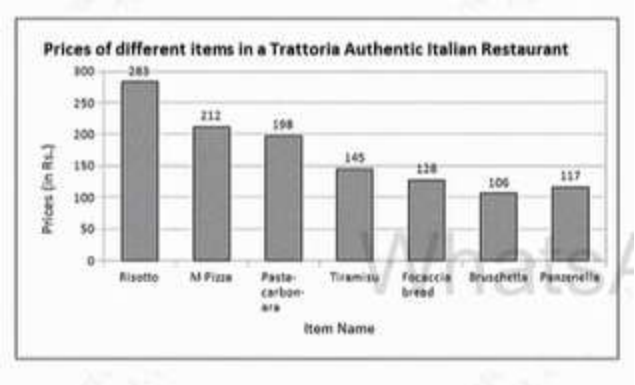

Directions for question: Read the following information and answer the question that follows

The below graph provides the prices (in Rs) of different items in Trattoria Authentic Italian Restaurant in Jaipur.

WhatsApp/Telegram +91-7075632061

Question: The price of Risotto is what percentage of price of Bruschetta? (approximately)

49. 275.5%

50. 236.2%

51. 267%

52. 282.4%

ANS:- Option C (267 %)

Q14.

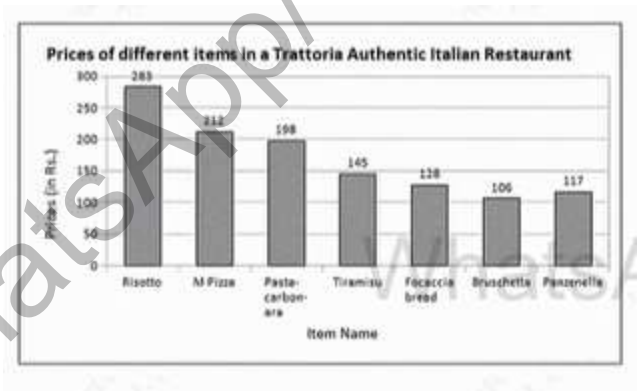

Directions for question: Read the following information and answer the question that follows

The below graph provides the prices (in Rs) of different items in Trattoria Authentic Italian Restaurant in Jaipur.

Question: What is the difference in price of four Focaccia bread and three Tiramisu?

53. Rs. 69

WhatsApp/Telegram +91-7075632061

54. Rs. 72

55. Rs. 75

56. Rs. 77

ANS:- Option D (77)

Q15.

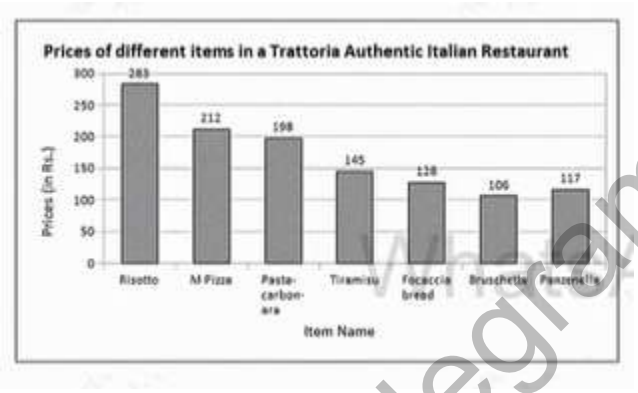

Directions for question: Read the following information and answer the question that follows

The below graph provides the prices (in Rs) of different items in Trattoria Authentic Italian Restaurant in Jaipur.

Question: What is the average price of Panzenella, Tiramisu and Pasta cabonara (Approx)?

57. Rs. 149.6

58. Rs. 153.3

59. Rs. 158.6

60. Rs. 163.3

ANS:- Option B (153.3)

WhatsApp/Telegram +91-7075632061

Q16. Which of the following will come in place of the question mark (?) in the following sequence so that it completes the sequence?

NBD, ODG, PFJ, QHM, (?)

61. RKO

62. RIP

63. RIO

64. RJP

ANS:- Option B (RIP)

Q17. If 'A' is in West of B', who is in North of 'C'. 'D' is in North-East of 'C' and North of 'E''F' is in South-East of 'C'. Then find the direction in which 'A' is located with respect to the 'F'?

65. South-West

66. North

67. North-West

68. West

ANS:- Option D (West)

Q18.

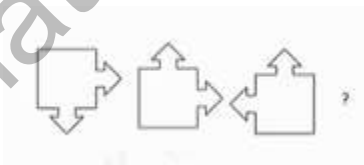

What will be the next figure in the above series?

WhatsApp/Telegram +91-7075632061

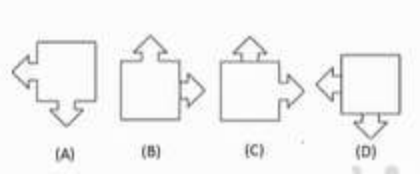

69. A

70. B

71. C

72. D

ANS:- Option A

Q19.

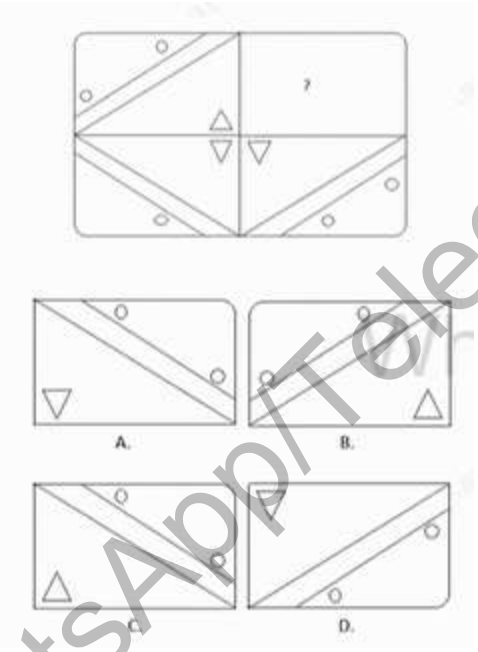

Which of the following will complete the figure given in the question?

73. (A)

74. (B)

75. (C)

76. (D)

WhatsApp/Telegram +91-7075632061

ANS:- Option C

Q20.

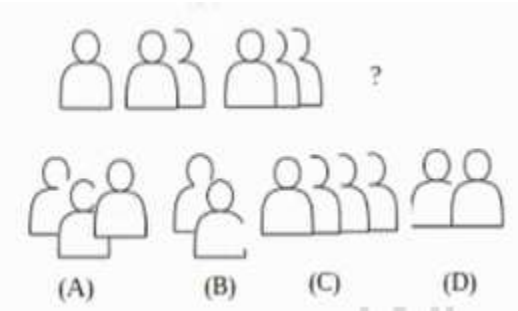

Which comes in the place of question mark?

77. A

78. B

79. C

80. D

ANS:- Option C

Q21. Answer the questions based on the information given below.

Consider the following six step process

Step (1): Divide by 3

Step (2): If greater than 25, go to Step (4) and continue from there, otherwise proceed to Step (3)

Step (3): Add 5

Step (4): Multiply with 4

Step (5): If less than 100 multiply with 2 otherwise proceed to step (6)

Step (6): Subtract 60

WhatsApp/Telegram +91-7075632061

If the input value 84 then what will be final result?

81. 64

82. 56

83. 48

84. 52

ANS:- Option D (52)

Q22. If **NUMBER** is coded as $&#8 and **BELT** is coded as #82% then what is the code for **BUTTER**?

85. #8228@

86. #*%%8@

87. $*%%8@

88. #&%%2@

ANS:- Option C ($*%%8@)

Q23. Statement: Shiva told the broker that he wanted a two-sharing flat in Bellyband area for immediate possession.

Which of the assumptions is implicit in the statement?

(1) Flats are available in the Bellyband area.

(II) Shiva will live there at least for a year.

(III) The broker will sell as per Shiva's requirement.

89. II and III both

90. Only I

WhatsApp/Telegram +91-7075632061

91. Only III

92. All I, II and III

ANS:- Option C (Only 3)

Q24. If government schools start appointing only PGTs, then most of the candidates preparing for the TET exam will be disappointed Such a reduction in the number of candidates will increase the chances for PG candidates

On which of the following assumptions does the conclusion drawn in the 1st sentence depend?

93. The school authorities will definitely take this decision.

94. Lesser number of PG candidates apply for the TET exam

95. Most candidates taking the TET exam have not done PG.

96. A PG degree is imperative for a teaching career

ANS:- Option C (Most candidates taking TET exam have not done PG.)

Q25. Statement A year after the fall of Nestle India. It had also changed its marketing and communications strategy thy hiring Fete Blackshaw for the new post of global head of digital and social media. Me Blackshaw, a newcomer to Nestlé, was recruited to help provide a fresh perspective.

Which of the following statements istare the assumption(s)?

I. Nestle aimed to package its communication smartly across platforms.

II. The new team will hela to achieve business objectives by developing and executing proactive external and internal communications and engagement programmes.

97. Only II

98. Only I

WhatsApp/Telegram +91-7075632061

99. Both and II

100. Neither I nor II

ANS:- Option C

Q26. Pratilipi has launched its books in audio format. There is not much to say as the feature is recent and still needs some traction. At present, audiobooks are only available in Hindi. Singh plans to add a new language every month from the last week of March.

Which of the following options cannot be concluded from the statement?

101. With time, audio books in other languages will also be there.

102. Audio books were not there from the beginning.

103. Audio books in Hindi will not be there in the future.

104. The audio books feature needs more improvement.

ANS:- Option C

Q27. **Statement:** in the essay writing competition, most of the students write in English.

Which of the following options can be concluded from the statement?

105. Some students write in English.

106. Mostly, it is students from English medium schools who appear in this competition.

107. In this competition, no student writes in a language other than English.

108. All the students who appear in this competition write essays in English.

ANS:- Option B

WhatsApp/Telegram +91-7075632061

Q28. A,P,R,S,X and Z are sitting in a row, not necessarily in that order. S and Z are in the centre. A and P are at the ends. R is sitting to the left of A. Who is to the right of p?

109. A

110. X

111. S

112. None of these

ANS:- Option A

Q29. Harry is taller than Garry and Barry is shorter than Garry Who is the tallest among them?

113. Garry

114. Harry

115. Barry

116. Cannot be determined

ANS:- Option B (harry)

Q30. In a five-storied building, where the topmost floor is numbered as 5. Megha lives on the 3rd floor and Kajal lives two floors below her. Nitin lives just above Jishnu. Which floor does Jishnu live in?

117. 2nd

118. 4th

119. 5th

WhatsApp/Telegram +91-7075632061

120. 1st

ANS:- Option A (2nd Floor)

Q31. Choose the option that meaningfully completes the sentence.

Having graduated from a prestigious law school, she embarked _____ a career in law.

121. in

122. on

123. at

124. towards

ANS:- Option D (towards)

Q32. Choose the option that meaningfully completes the sentence.

_____ students have written an e-mail

125. Each

126. Every

127. The

128. Them

ANS:- The Option C

WhatsApp/Telegram +91-7075632061

Q33. Choose the option that meaningfully completes the sentence.

_____ sailing towards the land, everyone on the shore became active.

129. While the boat was

130. When a boat be

131. Where boatings

132. Which is the boat

ANS:- Option A (While the boat was sailing)

Q34. Out of the four underlined phrases marked (A), (B), (C) and (D), choose the phrase which is wrong or inappropriate in the context of the sentence.

As they (A) continued the journey, Mr S was clearly getting tired. (B) but the family having function attend on (C) the next day (D)

133. A

134. B

135. C

136. D

ANS:- Option C

Q35. Out of the four underlined phrases marked (A), (B), (C) and (D), choose the phrase which is wrong or inappropriate in the context of the sentence.

Experts suggest that (A) you should take your car to a (8) service station at least (C) three days before you begining your journey (D)

137. A

WhatsApp/Telegram +91-7075632061

138. B

139. C

140. D

ANS:- Option B

Q36. Out of the four underlined phrases marked (A), (B), (C) and (D), choose the phrase which is wrong or inappropriate in the context of the sentence.

His secretary told me (A) that she was unable to tell us when (B) her boss would return back (C) from (D) London

141. A

142. B

143. C

144. D

ANS:- Option C

Q37. **Direction**: Identify if the underlined part in the below sentence is incorrect. if yes, choose the option which makes the sentence grammatically correct. If no, choose the option that is the same as the underlined part.

Love is sacred but love of the mother is the most sacred.

145. but love of the mother

146. but love of mothers

147. but the love of the mother

148. love of the mother

WhatsApp/Telegram +91-7075632061

ANS:- Option C

Q38. **Direction**: Identify if the underlined part in the below sentence is incorrect, If yes, choose the option which makes the sentence grammatically correct. If no, choose the option that is the same as the underlined part.

I do not <u>believe upon</u> anyone at the first meeting, especially in business.

149. believe upon

150. believe into

151. believe

152. believe in

ANS:- Option C (believe)

Q39. Choose the option with the correct punctuation.

153. The boys however, had a completely different opinion.

154. The boys, however, had a completely different opinion.

155. The boys, however had a completely different opinion.

156. The boys however had a completely different opinion.

ANS:- Option C

Q40. Choose the option with the correct punctuation

WhatsApp/Telegram +91-7075632061

157. "The engine needs a change of oil the mechanic told me.

158. The engine need's a change of oil the mechanic told me.

159. "The engine needs a change of oil, the mechanic told me.

160. "The engine needs a change of oil, the mechanic told me.

ANS:- Option C

Q42. **Direction**. Out of the words/phrases given below, the position of 1 is fixed. Choose the most logical order of the remaining words/phrases to construct a coherent sentence.

1. Dolphins are

P. highly social animals, often

Q. greatly between species and locations

R. dozen individuals, though

S. pod sizes and structures vary

T. living in pods of up to a

161. PQRST

162. QRSTP

163. PTRSQ

164. SRTOP

ANS:- Option C

Q42. Choose the most logical order of the given sentences to construct a coherent paragraph.

WhatsApp/Telegram +91-7075632061

A. The stump is about 2 feet in diameter at the waterline and stands approximately 4 feet above the water. Its surface has been bleached white by the elements.

B. Fontinalis, a moss present in the waters of Crater Lake at a depth of 394 feet, also grows on the Old Man of the Lake, the only place the moss is found near the surface.

C. The Old Man of the Lake is a 30-foot tall tree stump, most likely a hemlock that has been bobbing vertically in Oregon's Crater Lake since at least 1896.

D. The exposed end of the floating tree is splintered and wom but wide and buoyant enough to support a person's weight.

165. CABD

166. BDAC

167. BACD

168. CADB

ANS:- Option A

Q43. **Direction**: Read the passage grren below and answer the question that follows. There may be more than one question(s) based on the below passage.

There was once in the country of Alifbay, a sad city the saddest of cities a city so rumously sad that it had forgotten its name. it stood by a mournful sea full of glumfish, which were so miserable to eat that they made people belch with melancholy even though the skies were blue.

In the North of sad city stood mighty factories in which (so I'm told) sadness was actually manufactured, packaged and sere all over the world, which never seemed to get enough of it. Black smoke poured out of the chimneys of the sadness factories and hung over the city like bad news.

And in the depths of the city, beyond an old zone of ruined buildings that loocked like broken hearts, there lived a happy young fellow by the name of Haroun, the only child of the story teller Rashid Khalifa, whose cheerfulness was famous throughout that unhappy metropolis, and whose never-ending stream of tall, short and winding tales had earned him not one but two nick names. To his admirers he was Rashid the Ocean of Nations, as stuffed soth cheery stones as the sea of glumfish, but to his jealous rivals he was the Shah of Blah. To his wife,Soraya, Rashid was for many years as loving a husband as anyone could with for and during these years Haroun grew up in a home in which, instead misery and frowns, he had his father's ready laughter and his mother's sweet voice raised in song

WhatsApp/Telegram +91-7075632061

Question: What is manufactored in the city?

169. Black smoke

170. Melanocytes

171. Sadness

172. Cheerfulness

ANS:- Option C

Q44. **Direction**: Read the passage grren below and answer the question that follows. There may be more than one question(s) based on the below passage.

There was once in the country of Alifbay, a sad city the saddest of cities a city so rumously sad that it had forgotten its name. it stood by a mournful sea full of glumfish, which were so miserable to eat that they made people belch with melancholy even though the skies were blue.

In the North of sad city stood mighty factories in which (so I'm told) sadness was actually manufactured, packaged and sere all over the world, which never seemed to get enough of it. Black smoke poured out of the chimneys of the sadness factories and hung over the city like bad news.

And in the depths of the city, beyond an old zone of ruined buildings that loocked like broken hearts, there lived a happy young fellow by the name of Haroun, the only child of the story teller Rashid Khalifa, whose cheerfulness was famous throughout that unhappy metropolis, and whose never-ending stream of tall, short and winding tales had earned him not one but two nick names. To his admirers he was Rashid the Ocean of Nations, as stuffed soth cheery stones as the sea of glumfish, but to his jealous rivals he was the Shah of Blah. To his wife,Soraya, Rashid was for many years as loving a husband as anyone could with for and during these years Haroun grew up in a home in which, instead misery and frowns, he had his father's ready laughter and his mother's sweet voice raised in song

Question: Who, in the story is the Shah of Blah?

173. Soraya

174. Rashid

175. Haroun

176. Alifbay

WhatsApp/Telegram +91-7075632061

ANS:- Option C

Q45. **Direction**: Read the passage grren below and answer the question that follows. There may be more than one question(s) based on the below passage.

There was once in the country of Alifbay, a sad city the saddest of cities a city so rumously sad that it had forgotten its name. it stood by a mournful sea full of glumfish, which were so miserable to eat that they made people belch with melancholy even though the skies were blue.

In the North of sad city stood mighty factories in which (so I'm told) sadness was actually manufactured, packaged and sere all over the world, which never seemed to get enough of it. Black smoke poured out of the chimneys of the sadness factories and hung over the city like bad news.

And in the depths of the city, beyond an old zone of ruined buildings that loocked like broken hearts, there lived a happy young fellow by the name of Haroun, the only child of the story teller Rashid Khalifa, whose cheerfulness was famous throughout that unhappy metropolis, and whose never-ending stream of tall, short and winding tales had earned him not one but two nick names. To his admirers he was Rashid the Ocean of Nations, as stuffed soth cheery stones as the sea of glumfish, but to his jealous rivals he was the Shah of Blah. To his wife,Soraya, Rashid was for many years as loving a husband as anyone could with for and during these years Haroun grew up in a home in which, instead misery and frowns, he had his father's ready laughter and his mother's sweet voice raised in song

Question: What according to the passage are broken hearts?

177. Ruined buildings

178. City of Alifbay

179. People of the sad city

180. The family members of Haroun

ANS:- Option A

Q1. If an object travels at 5 feet per sec, how many feet does it travel in one hour?

a. 300

WhatsApp/Telegram +91-7075632061

b. 720
c. 1800
d. 18000

ANS:- Option D

Q2. If Ms. Pobtained a score of 492 out of 600 in a game, calculate her percentage of score in that game?

a. 86%
b. 89%
c. 82%
d. 94%

ANS:- Option C (82%)

Q3. What is value of 10% of 20% of 30% of 125?

a. 1/2
b. 1/4
c. 3/4
d. 2/3

ANS:- Option C (3/4)

Q4. The number A is 25% more than B. Find the ratio of A to (A + B)

a. 4 : 3
b. 3 : 2
c. 5 : 9
d. 5 : 7

ANS:- Option C

Q5. Two pipes can together fill a tank in 4 hours. One of them alone takes 10 hours to fill the tank. Find the time taken by the other pipe to fill the tank, if it's working alone.

a. 3/10 hours
b. 3/20 hours
c. 10/3 hours
d. 20/3 hours

ANS:- Option D (20/3 Hours)

WhatsApp/Telegram +91-7075632061

Q6. What is the smallest number which has exactly 8 factors?

a. 16
b. 24
c. 30
d. 64

ANS:- Option C

Q7. A pipe can empty a tank of capacity 32,000 litres in 8 hours. In one hour how much quantity of water will flow away.

a. 3,000 litres
b. 6,000 litres
c. 4,000 litres
d. 5,000 litres

ANS:- Option C (4000 litres)

Q8.

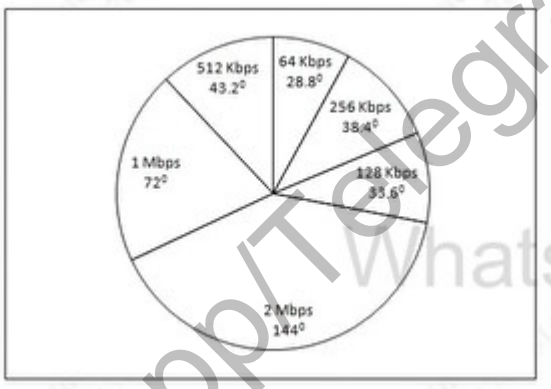

Direction: The question is based on the pie chart given below.
Share of Revenue obtained from each type (by capacity) of connection sold by VSNL out of total revenue of VSNL from sales of connections (for the year 2001)

Total Revenue from sale of connections by VSNL in 2001 = Rs 15 lakh
Total number of connections = 10000
Question: If VSNLs revenue from sales of 1 Mbps-connections in 2000 was Rs. 2.20,000, then what is the percentage increase in the same from 2000 to 20017?

a. 36.36%
b. 33.33%
c. 28.56%
d. 23.21%

ANS:- Option A

WhatsApp/Telegram +91-7075632061

Q9.

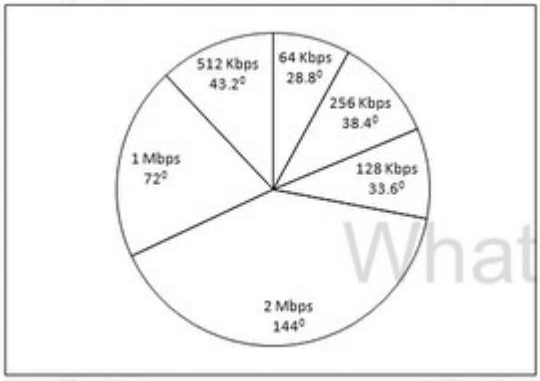

Direction: The question is based on the pie chart given below.
Share of Revenue obtained from each type (by capacity) of connection sold by VSNL out of total revenue of VSNL from sales of connections (for the year 2001)

Total Revenue from sale of connections by VSNL in 2001 = Rs 15 lakh
Total number of connections = 10000
Question: VSNL revenue from 2 Mops connection is what percentage of the revenue from 512 Kbps connections in 2000 given that the revenue from 2 Mbps connections has increased by 25% and that of 512 Kbps by 20% from 2000 to 20017

a. 220%
b. 320%
c. 420%
d. 347%

ANS:- Option B

Q10. **Direction:** Study the following table and answer the questions given below it.
The following table gives information about the current market price, high and low price of 52 weeks and the dividend percentage for the selected companies.

The Stock Market Data for Selected Companies

Company	Current Market Price (Rs)	High Last 52 Weeks (Rs)	Low Last 52 Weeks (Rs)	Dividend (%)
SLT	6.90	23.00	6.00	25
SIF	16.00	61.21	15.00	29
WIP	12.50	17.00	10.00	20
INF	18.00	31.29	13.00	20
HFC	10.20	12.80	6.75	10
MAF	22.50	36.00	17.00	25

Question: The absolute difference in the 52-week high and low onces is the lowest for which of the company given in options.

a. SLT
b. MAF
c. WIP

WhatsApp/Telegram +91-7075632061

d. HFC

ANS:- Option D (HFC)

Q11. **Direction:** Study the following table and answer the questions given below it.
The following table gives information about the current market price, high and low price of 52 weeks and the dividend percentage for the selected companies.

The Stock Market Data for Selected Companies				
Company	Current Market Price (Rs)	High Last 52 Weeks (Rs)	Low Last 52 Weeks (Rs)	Dividend (%)
SLT	6.90	23.00	6.00	25
SIF	16.00	61.21	15.00	29
WIP	12.50	17.00	10.00	20
INF	18.00	31.29	13.00	20
HFC	10.20	12.80	6.75	10
MAF	22.50	36.00	17.00	25

Question: How much per cent lower 52 week high is the low price for INF (approxmiately)?

a. 58%
b. 61%
c. 62%
d. 66%

ANS:- Option C (62%)

Q12. **Direction:** Study the following table and answer the questions given below it.
The following table gives information about the current market price, high and low price of 52 weeks and the dividend percentage for the selected companies.

The Stock Market Data for Selected Companies				
Company	Current Market Price (Rs)	High Last 52 Weeks (Rs)	Low Last 52 Weeks (Rs)	Dividend (%)
SLT	6.90	23.00	6.00	25
SIF	16.00	61.21	15.00	29
WIP	12.50	17.00	10.00	20
INF	18.00	31.29	13.00	20
HFC	10.20	12.80	6.75	10
MAF	22.50	36.00	17.00	25

Question: The ratio of 52 week high price to the current price is the second highest for which of the company given in optionns?

a. SLT
b. WIP
c. SIF
d. MAF

ANS:- Option A (SLT)

WhatsApp/Telegram +91-7075632061

Q13.

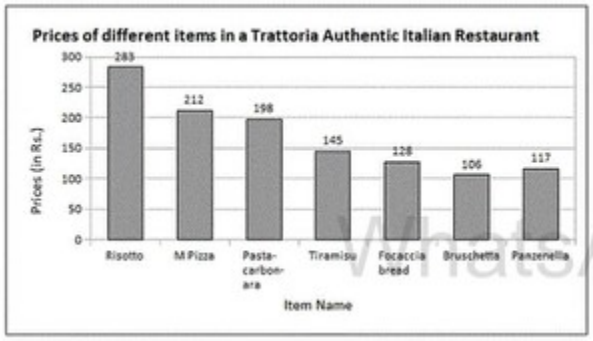

Directions for question: Read the following information and answer the question that follows

The below graph provides the prices in Rs) of different items in Trattoria Authentic Italian Restaurant in Jaipur.

Question: The price of Risotto is what percentage of price of Bruschetta? (approximately)

a. 275.5%
b. 236.2%
c. 267%
d. 282.4%

ANS:- Option C

Q14.

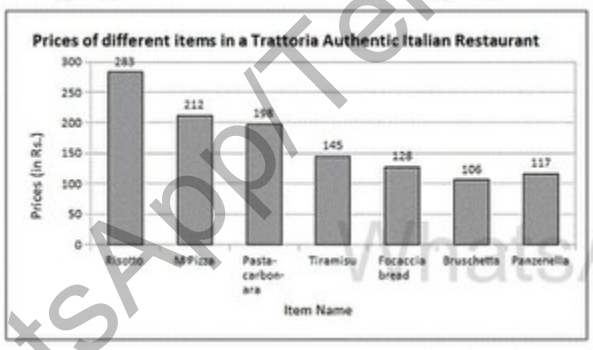

Directions for question: Read the following information and answer the question that follows

The below graph provides the prices in Rs) of different items in Trattoria Authentic Italian Restaurant in Jaipur.

Question: What is the difference in prices of four Focaccia bread and three Tiramisu?

a. Rs. 69
b. Rs. 72
c. Rs. 75
d. Rs. 77

ANS:- Option D (77)

WhatsApp/Telegram +91-7075632061

Q15.

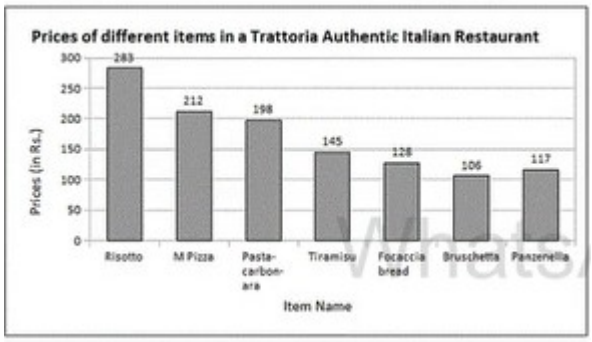

Directions for question. Read the following information and answer the question that follows.
The below graph provides the prices (in Rs) of different items in Trattoria Authentic Italian Restaurant in Jaipur

Question: What is the average price of Panzenella. Tiramisu and Pasta carbonara (Approx)?

a. Rs. 149.6
b. Rs. 153.3
c. Rs. 158.6
d. Rs. 163.3

ANS:- Option B (153.3)

Q16. **Question**: What is the average price of Panzenella. Tiramisu and Pasta carbonara (Approx)?

a. Rs. 149.6
b. Rs. 153.3
c. Rs. 158.6
d. Rs. 163.3

ANS:- Option B

Q17. Which of the following will come in place of the question mark (?) in the following sequence so that it completes the sequence?
NBD, ODG, PFJ, QHM, (?)

a. RKO
b. RIP

WhatsApp/Telegram +91-7075632061

c. RIQ
d. R.JP

ANS :- Option B (RIP)

Q18.

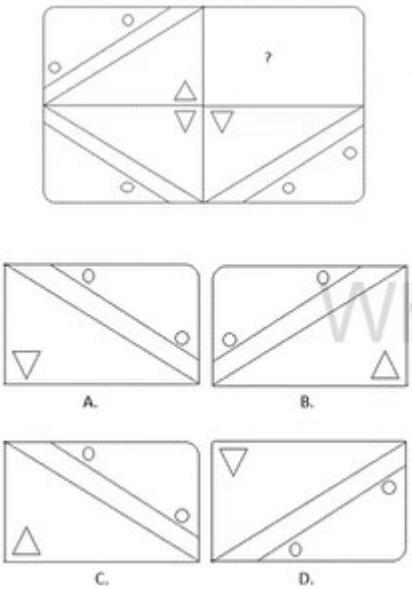

Which of the following will complete the figure given in the question?

a. (A)
b. (B)
c. (C)
d. (D)

ANS :- Option C

Q19.

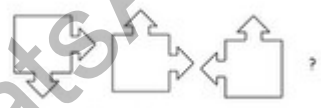

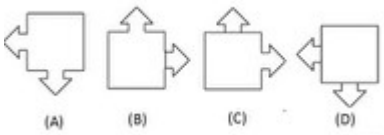

What will be the next figure in the above series?

WhatsApp/Telegram +91-7075632061

a. (A)
b. (B)
c. (C)
d. (D)

ANS :- Option A

Q20.

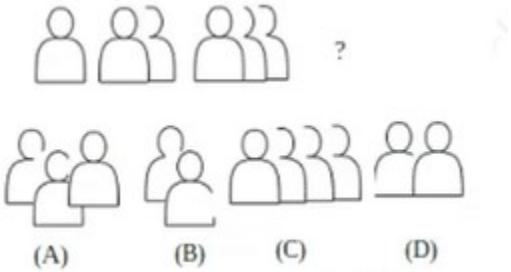

Which comes in the place of question mark?

a. (A)
b. (B)
c. (C)
d. (D)

ANS :- Option C

Q21. Answer the questions based on the information given below.
Consider the following six step process
Step (1) Divide by 3
Step (2) If greater than 25, go to Step (4) and continue from there, otherwise proceed to Step (3)
Step (3) Add 5
Step (4) Multiply with 4
Step (5) If less than 100 multiply with 2 otherwise proceed to step (6)
Step (6) Subtract 60
If the input value 84 then what will be final result?

a. 64
b. 56
c. 48
d. 52

ANS:- Option D(52)

WhatsApp/Telegram +91-7075632061

Q22. In a certain code language **MANI** is written as @#$&, **CAMERA** is written as *#@%!#. How can we write **AMERICA** in that code?

a. #@%!&*#
b. #@!&%$#
c. #$@!&%#
d. #$@!*&#

ANS :- Option B

Q23. If government schools start appointing only PGTs then most of the candidates preparing for the TET exam will be disappointed Such a reduction in the number of candidates will increase the chances for PG candidates

On which of the following assumptions does the conclusion drawn in the 1st sentence depend?

a. The school authorities will definitely take this decision.
b. Lesser number of PG candidates apply for the TET exam
c. Most candidates taking the TET exam have not done PG.
d. A PG degree is imperative for a teaching career

ANS :- Option C (Most candidates taking TET exam have not done PG.)

Q24. **Statement:** A large number of people in China are diagnosed with the fatal Coronavirus. Which of the suggested courses of action logically follow(s) for pursuing?

(I) India should intensify measures to check passengers who have recently travelled to China, for the life threatening Coronavirus.

(II) Passengers travelling by train should be given training on how to tackle the virus.

a. Only II
b. Only I
c. Both I and II
d. Neither I nor II

ANS :- Option B

Q25. Global Warming is the term used to describe the gradual increase in the average temperature of the Earth's atmosphere and its oceans, a change that is believed to be permanently changing the Earth's climate

WhatsApp/Telegram +91-7075632061

Which of the following statements support(s) the argument strongly?
1. There is a great debate among many people, and sometimes in the news, on whether global warming is real
II. The average temperature of the Earth has risen between 0.4 and 0.8 °C over the past 100 years
III. The rising sea levels are due to the melting of the polar ice caps.

a. Only I
b. I and III
c. Only II
d. II and ill

ANS :- Option C

Q26. Statement: A year after the fall of Nestlé india, it had also changed its marketing and communications strategy hiring Pete Blackst global head of digital and social media. Mr Blackshaw, a newcomer to Nestle, was recruited to help provide a fresh

Which of the following statements is/are the assumption(s)?
I. Nestle armed to package its communication amartly acruzes platforms
II. The new team will help to achieve business objectives by developing and executing proactive externnal and internal communications and engagement programmes.

a. Only ll
b. Only l
c. Both l and ll
d. Neither I nor II

ANS :- Option C

Q27. Statement: in the essay writing competition, most of the students write in English
Which of the following options can be concluded from the statement?

a. Some students write in English.
b. Mostly, it is students from English medium schools who appear in this competition.
c. In this competition, no student writes in a language other than English.
d. All the students who appear in this competition write essays in English

ANS :- Option B

WhatsApp/Telegram +91-7075632061

Q28. Harry is taller than Garry and Barry is shorter than Garry. Who is the tallest among them?

a. Garry
b. Harry
c. Barry
d. Cannot be determined

ANS :- Option B

Q29. Four friends A, B, C and D are sitting around a square table, facing inside, A is sitting beside B and opposite to C. Which of the following is definitely true?

a. D is sitting immediate right of A
b. D is sitting Immediate left of A
c. D is sitting immediate left of C
d. D is sitting opposite to B

ANS :- Option B

Q30. A,P,R,S,X and Z are sitting in a row, not necessarily in that order. S annd Z are in the centre. A and P are at the ends. R is sittinng to the left of A. Who is to the right of P?

a. A
b. X
c. S
d. None of these

ANS :- Option A

Q31. Choose the option that meaningfully completes the sentence.
Having graduated from a prestigious law school, she embarked _____ a career in law.

a. in
b. onn
c. at
d. towards

ANS :- Option D(towards)

Q32. Choose the option that meaningfully completes the sentence.

WhatsApp/Telegram +91-7075632061

Under the Lemming effect, people exhibit a certain kind of behaviour for _____ other than the fact that a majority of their peers do so.

a. no reason
b. some reason
c. any reasons
d. the only reason

ANS :- Option A

Q33. Choose the option that meaningfully completes the sentence.
_____ sailing towards the land, everyone o the shore became active.

a. While the boat was
b. When a boat be
c. Where boatings
d. Which is the boat

ANS :- Option A

Q34. Out of the four underlined phrases marked (A), (B), (C) and (D), choose the phrase which is wrong or inappropriate in the context of the sentence
That whole matter (A) is still (B) a 100 very much (C) under investigation (D)

a. A
b. B
c. C
d. D

ANS :- Option C

Q35. Out of the four underlined phrases marked (A), (B), (C) and (D), choose the phrase which is wrong or inappropriate in the context of the sentence
<u>As they.</u> (A) contiued the journey. Mr S <u>was clearly getting tired</u>. (B) but the family <u>having function attend on</u> (C) <u>the next day</u> (D)

a. A
b. B
c. C
d. D

ANS :- Option C

WhatsApp/Telegram +91-7075632061

Q36. Out of the four underlined phrases marked (A), (B), (C) and (D), choose the phrase which is wrong or inappropriate in the context of the sentence
Do not take things that don't belong to you (A) without permission. This includes office supplies. (B) food of the refrigerator. (C) or other items in the (D) office.

a. A
b. B
c. C
d. D

ANS :- Option A

Q37. Direction: Identify if the underlined part in the below sentence is incorrect. If yes, choose the option which makes the sentence grammatically correct. If no, choose the option that is the same as the underlined part. I do not believe upon anyone at the first meeting, especially in business.

a. believe upon
b. believe into
c. Obelieve
d. believe in

ANS :- Option C

Q38. Direction: identify if the underlined part in the below sentence is incorrect. If yes, choose the option which makes the sentence grammatically correct. If no, choose the option that is the same as the underlined part.
Love is sacred but love of the mother is the most sacred

a. but love of the mother
b. but love of mothers
c. but the love of the mother
d. love of the mother

ANS :- Option C

WhatsApp/Telegram +91-7075632061

Q39. Choose the option with the correct punctuation.

a. The boys however, had a completely different opinion.
b. The boys, however, had a completely different opinion.
c. The boys, however had a completely different opinion.
d. The boys however had a completely different opinion.

ANS :- Option C

Q40. Choose the option with the correct punctuation.

a. "The engine needs a change of oil the mechanic told me.
b. "The engine need's a change of oil," the mechanic told me
c. "The engine needs a change of oil, the mechanic told me.
d. "The engine needs a change of oil, the mechanic told me.

ANS :- Option C

Q41. Direction: Out of the words/phrases given below, the position of 1 is fixed. Choose the most logical order of the remaining words/phrases to construct a coherent sentence.

1. Franklin Roosevelt

P. in 1928
Q. as the governor
R. of New York
S. was elected

a. PQRS
b. SQRP
c. RPSQ
d. SRPQ

ANS :- Option B

Q42. Choose the most logical order of the given sentences to construct a coherent paragraph

A. Their views are often diametrically opposed to that of the older generation, often in variance with any views held by anybody else
B. With the burgeoning of the wired world, the workplace is bulging with young and brilliant princes of panache
C. Despite this, they have become invaluable to the IT-driven economy of today.
D. Their talent is packed with potential, having amassed skills in technical areas today often before they have cleared their teens.
E. The challenge is to source, hire, deploy and bind them to the organization with hoops of steel

ANS :- Option B

WhatsApp/Telegram +91-7075632061

Q43. **Direction:** Read the passage given below and answer the question that follows. There may be more than one question(s) based on the below passage

There was once in the country of Alifbay a sad city, the saddest of cities, a city so rinously sad that it had forgotten its name stood by a mournful sea full of glumfish, which were so miserable to eat that they made people beich with melancholy even though the skies were blue

In the North of said city stood mighty factories in which (so I'm told) sadness was actually manufactured, packaged and sent all over the world, which never seemed to get enough of it. Black smoke poured out of the chimneys of the sadness factones and hung over the city like bad news

And in the depths of the city, beyod an old zone of ruined buildings that looked like broken hearts, there lived a happy young fellow by the name of Haroun, the only child of the story teller Rashid Khalifa, whose cheerfulness was famous throughout that unhappy metropolis and whose never-ending stream of tall short and winding tales had earned him not one but two nick names. To his adminers he was Rashid the Ocean of Notions, as stuffed with cheery stones as the sea of glumfish but to his jealous rivals he was the Shah of Blah. To his wife Soraya Rashid was for many years as loving a husband as anyone could with for and during these years Haroun grew up in a home in which, instead misery and frowns, he had this father's ready laughter and his mothers sweet voice raised in sang

Question:Question: What is manufactured in the city

a. Black smoke
b. Melanocytes
c. Sadness
d. Cheerfulness

ANS :- Option C

Q44. **Direction:** Read the passage given below and answer the question that follows. There may be more than one question(s) based on the below passage

There was once in the country of Alifbay a sad city, the saddest of cities, a city so rinously sad that it had forgotten its name stood by a mournful sea full of glumfish, which were so miserable to eat that they made people beich with melancholy even though the skies were blue

In the North of said city stood mighty factories in which (so I'm told) sadness was actually manufactured, packaged and sent all over the world, which never seemed to get enough of it. Black smoke poured out of the chimneys of the sadness factones and hung over the city like bad news

And in the depths of the city, beyod an old zone of ruined buildings that looked like broken hearts, there lived a happy young fellow by the name of Haroun, the only child of the story teller Rashid Khalifa, whose cheerfulness was famous throughout that unhappy metropolis and whose never-ending stream of tall short and winding tales had earned him not one but two nick

WhatsApp/Telegram +91-7075932061

names. To his adminers he was Rashid the Ocean of Notions, as stuffed with cheery stones as the sea of glumfish but to his jealous rivals he was the Shah of Blah. To his wife Soraya Rashid was for many years as loving a husband as anyone could with for and during these years Haroun grew up in a home in which, instead misery and frowns, he had this father's ready laughter and his mothers sweet voice raised in sang

Question: Who in the story is the Shah of Blah

a. Soraya
b. Rashid
c. Haroun
d. Alifbay

ANS :- Option C

Q45. **Direction:** Read the passage given below and answer the question that follows. There may be more than one question(s) based on the below passage

There was once in the country of Alifbay a sad city, the saddest of cities, a city so rinously sad that it had forgotten its name stood by a mournful sea full of glumfish, which were so miserable to eat that they made people beich with melancholy even though the skies were blue

In the North of said city stood mighty factories in which (so I'm told) sadness was actually manufactured, packaged and sent all over the world, which never seemed to get enough of it. Black smoke poured out of the chimneys of the sadness factones and hung over the city like bad news

And in the depths of the city, beyod an old zone of ruined buildings that looked like broken hearts, there lived a happy young fellow by the name of Haroun, the only child of the story teller Rashid Khalifa, whose cheerfulness was famous throughout that unhappy metropolis and whose never-ending stream of tall short and winding tales had earned him not one but two nick names. To his adminers he was Rashid the Ocean of Notions, as stuffed with cheery stones as the sea of glumfish but to his jealous rivals he was the Shah of Blah. To his wife Soraya Rashid was for many years as loving a husband as anyone could with for and during these years Haroun grew up in a home in which, instead misery and frowns, he had this father's ready laughter and his mothers sweet voice raised in sang

Question: What according to the passage are broken hearts?

a. Ruined buildings
b. City of Alifbay
c. People of the sad city
d. The family members of Haroun

ANS :- Option A (ruined buildings)

WhatsApp/Telegram +91-7075632061