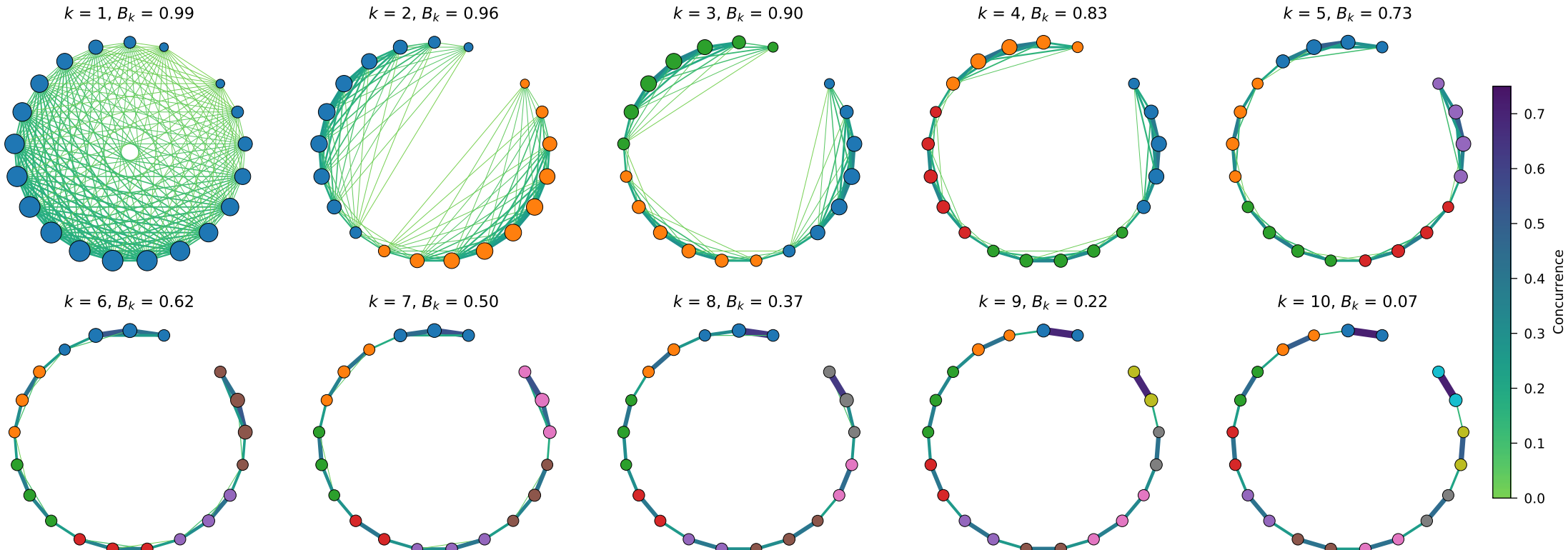
k = 1, B_k = 0.99
k = 2, B_k = 0.96
k = 3, B_k = 0.90
k = 4, B_k = 0.83
k = 5, B_k = 0.73
k = 6, B_k = 0.62
k = 7, B_k = 0.50
k = 8, B_k = 0.37
k = 9, B_k = 0.22
k = 10, B_k = 0.07
Concurrence
0.0
0.1
0.2
0.3
0.4
0.5
0.6
0.7