Assignment 4 Data Structures I COMP-SCI 303

Immanuel Olaoye

1) Drew an expression tree corresponding to each of the following

a)

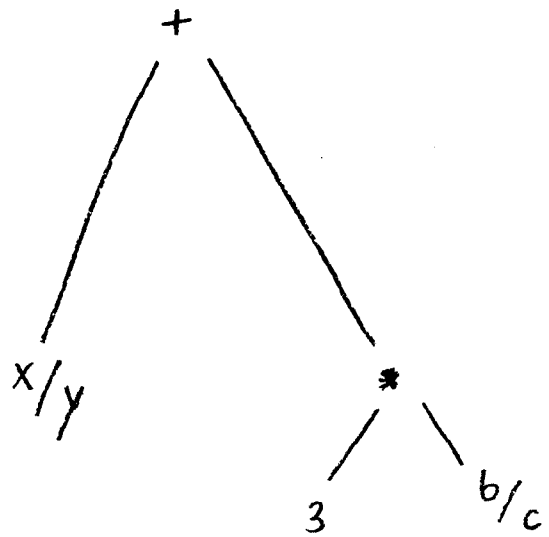

Inorder traversal is: x/y + 3 * b/c

b)

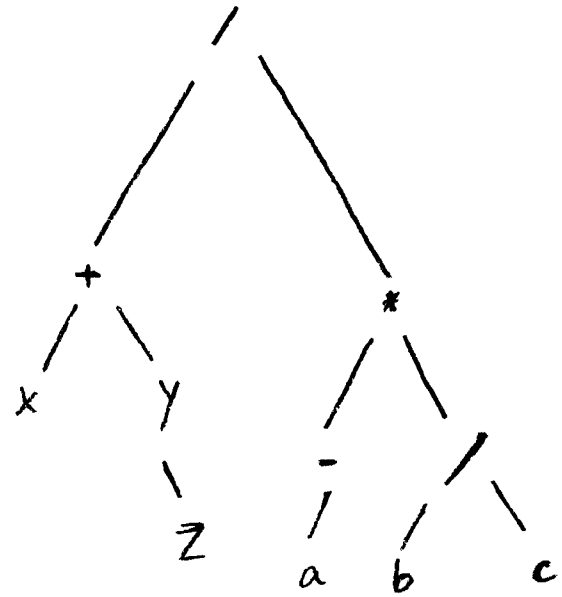

Expression tree for post order traversal

c)

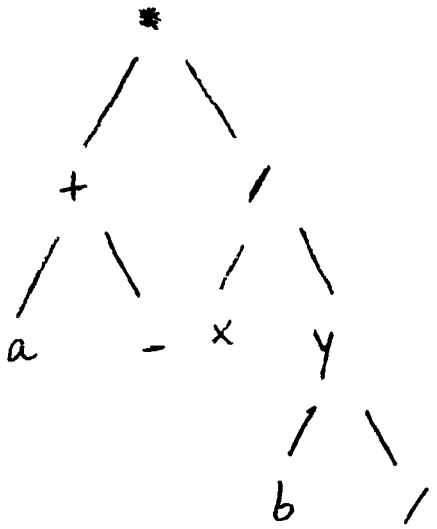

Expression tree for the given preorder traversal

Immanuel Olaoye

2) Consider the output of a to_string method below and show the tree that would be built by the following data lines is the binary search tree.

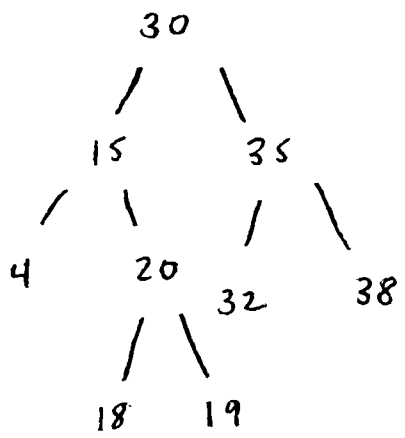

<u>Tree</u>: