PEARSON

edurite

Keep Learning, Get Growing

KG 1 & 2

CBSE

Worksheets

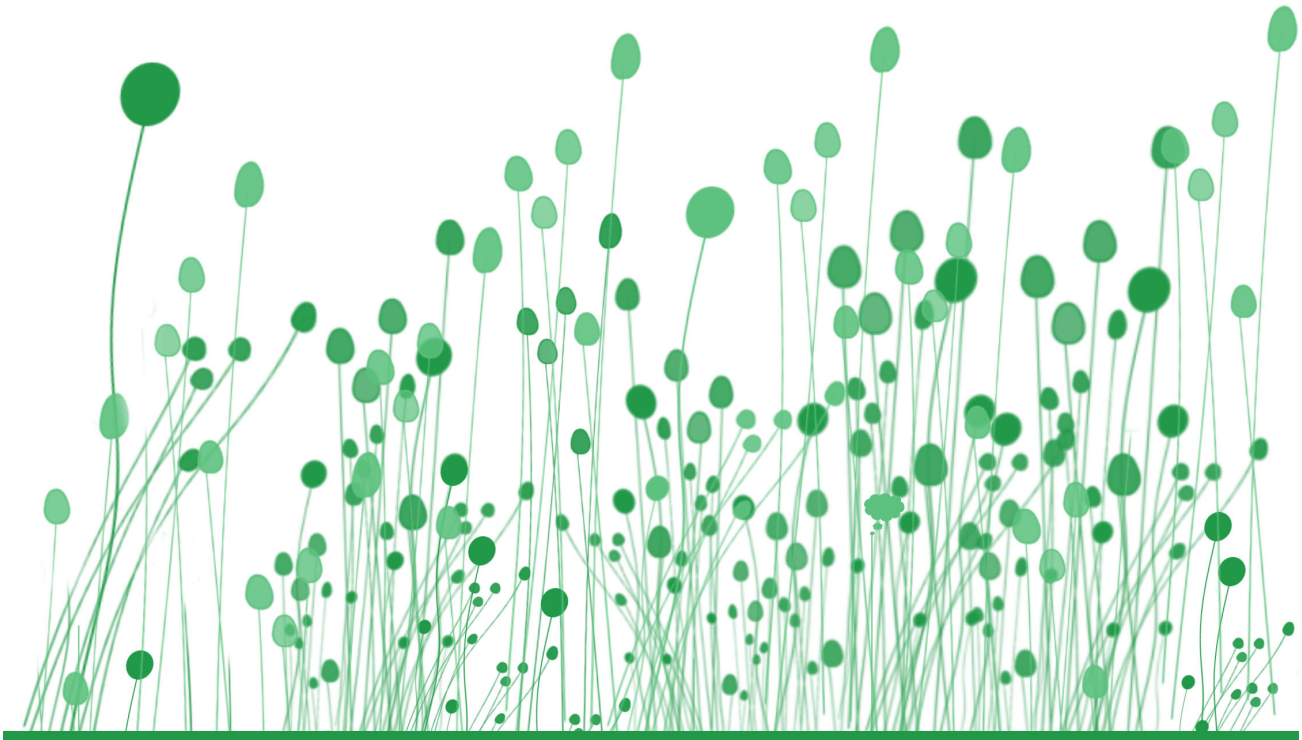

Referance link :

www.edurite.com

cbse.edurite.com

boards.edurite.com

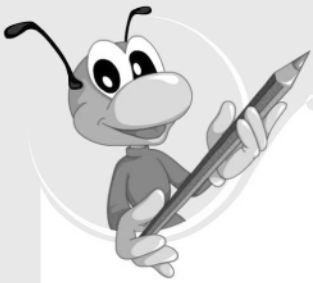

Manners Matter

Subject: English Class: KG - I

Name: .....

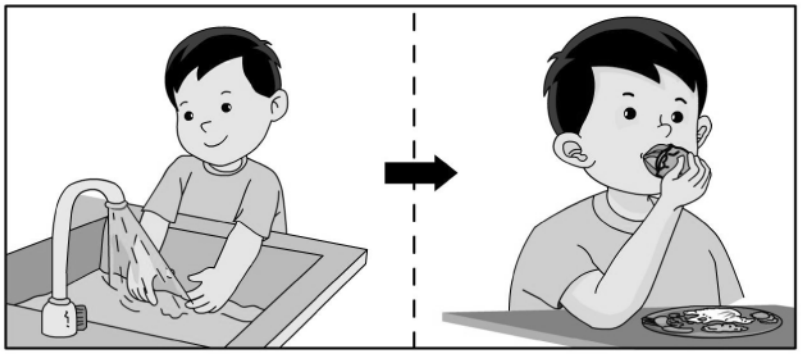

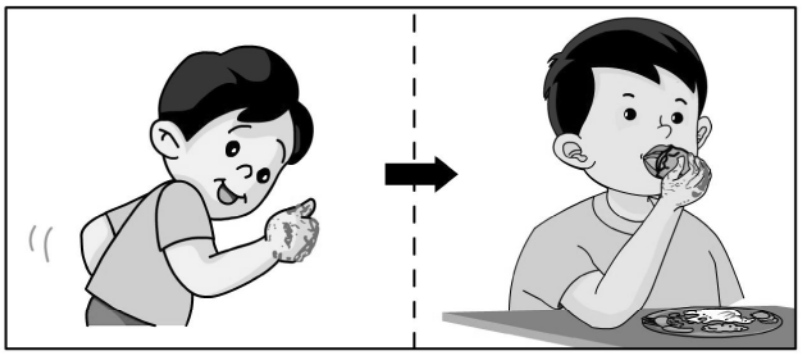

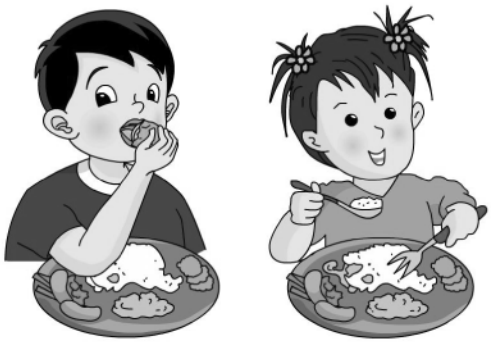

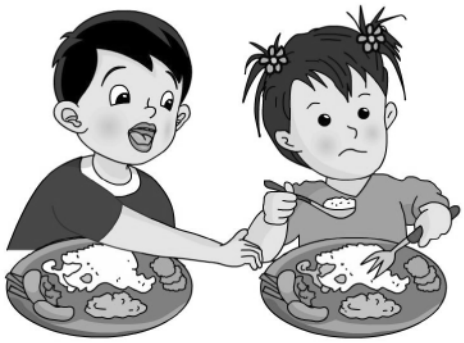

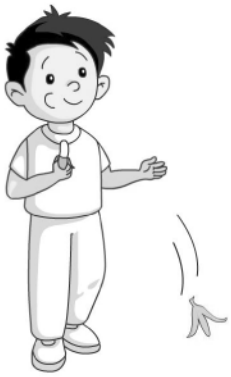

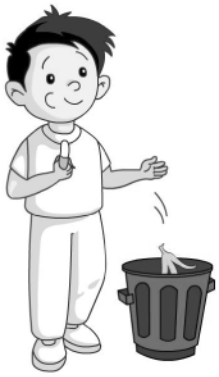

Observe the given illustrations and tick the correct actions.

Paste Sticker Here

Learning Outcome: Recognises correct actions and develops good manners

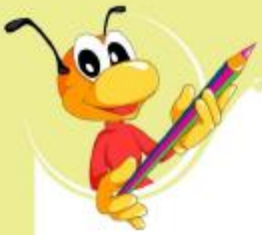

Dot to Dot

Subject: English Class: KG - I

Name: .....

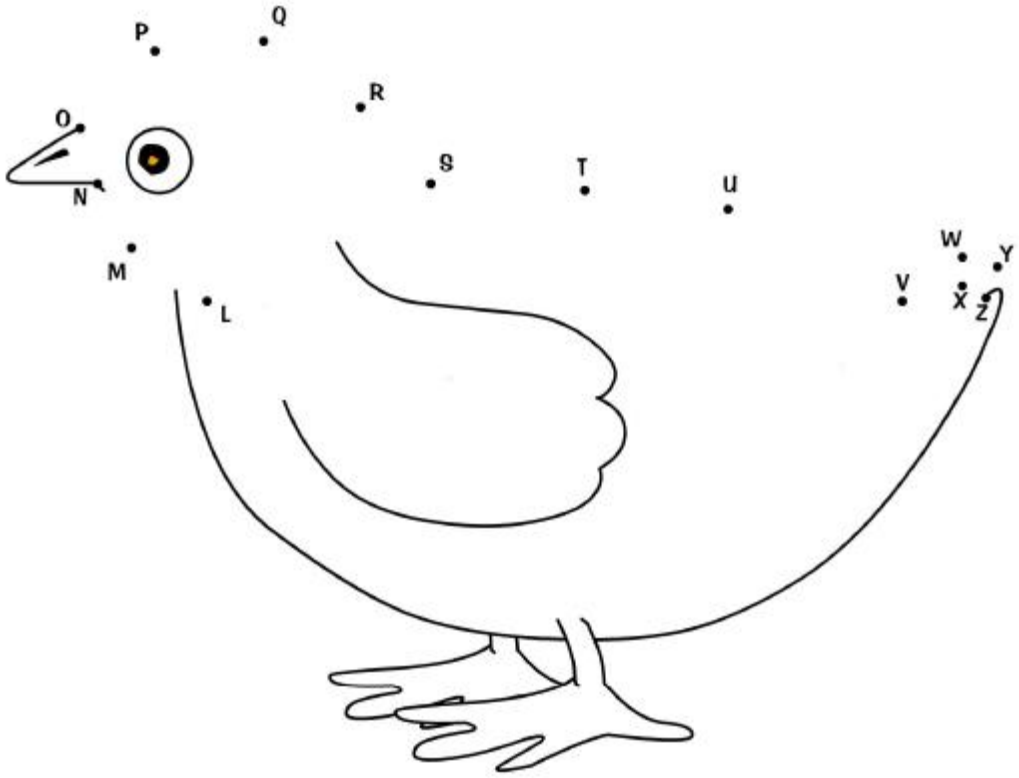

1

Join the dots from 'L' to 'Z' in a sequence and colour the picture.

Paste Sticker Here

edunte

Learning Outcome: Recognises the sequence of letters from 'L' to 'Z'

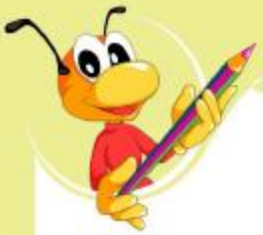

To Eat or Not

Subject: English Class: KG - I

Name: .....

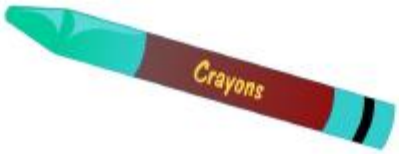

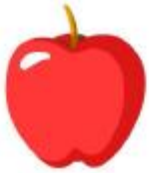

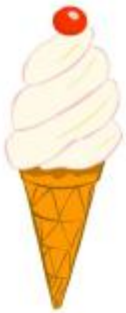

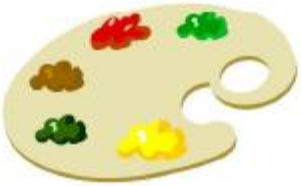

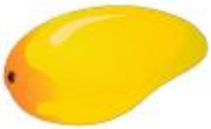

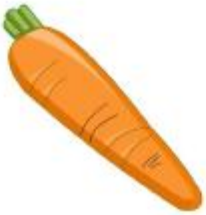

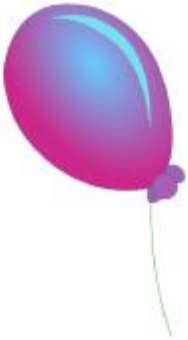

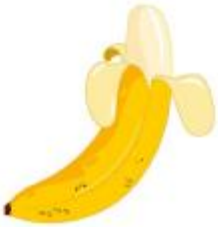

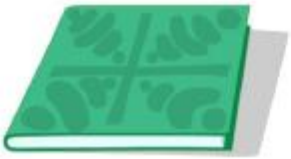

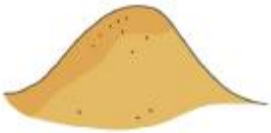

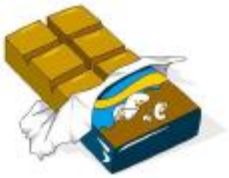

3

Look at the given pictures and circle the things that can be eaten.

Paste Sticker Here

edunte

Learning Outcome: Differentiates between edible and inedible items

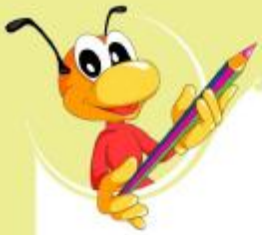

Picture and Sound

Subject: English Class: KG - I

Name: .....

4

Circle the pictures that begin with the given letter sound.

A	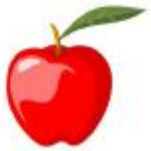	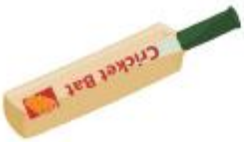	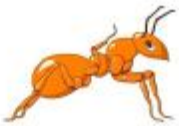
B	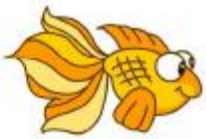	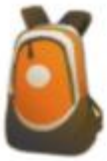	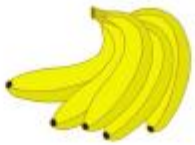
C	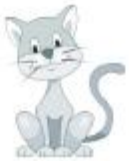	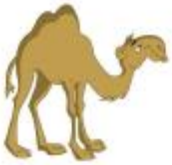	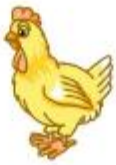
D	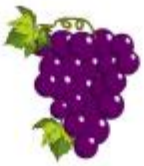	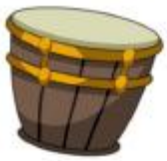	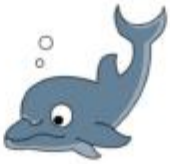
E	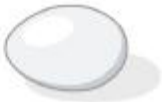	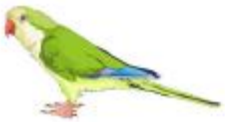	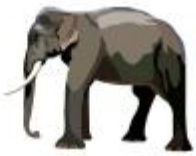
F	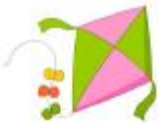	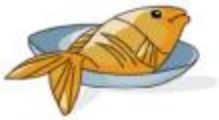	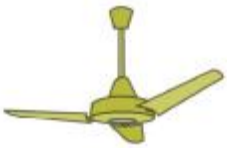

Paste Sticker Here

edurite

Learning Outcome: Recognises the names of the given pictures and identifies their beginning sounds

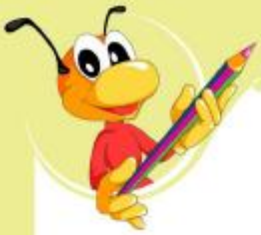

Spotted

Subject: English Class: KG - I

Name: .....

5

Circle the animals that have spots on them.

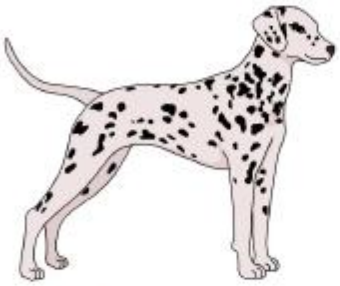

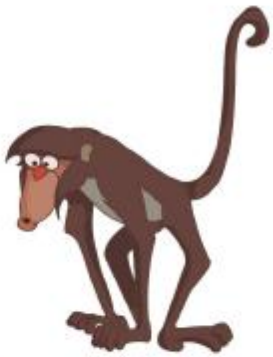

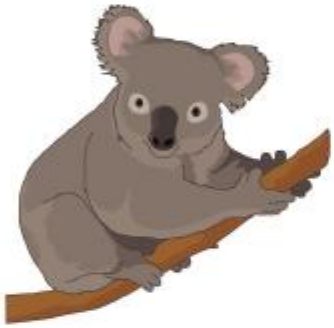

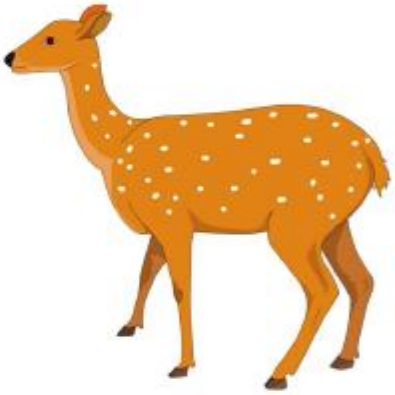

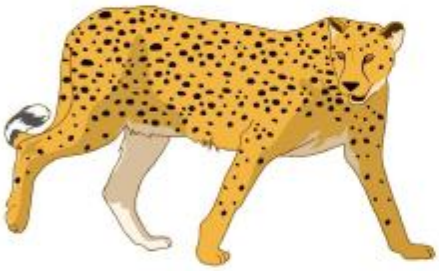

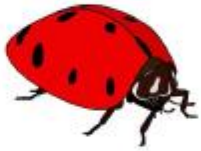

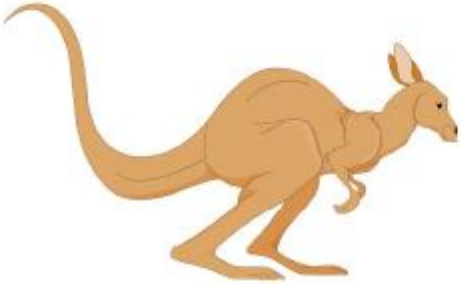

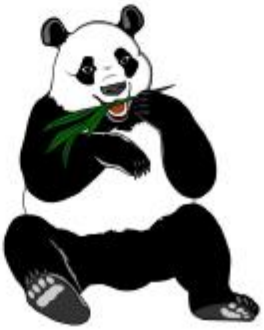

Paste Sticker Here

edunte

Learning Outcome: Identifies the animals with spots

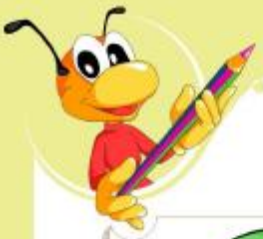

Patterns

Subject: English Class: KG - I

Name: .....

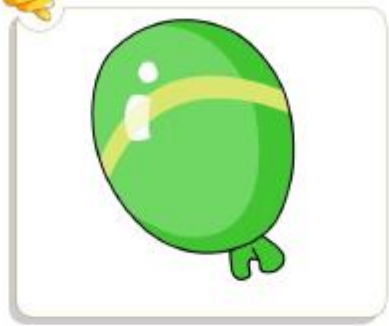

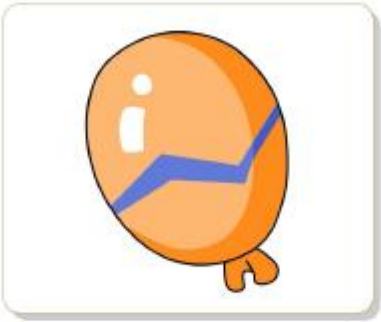

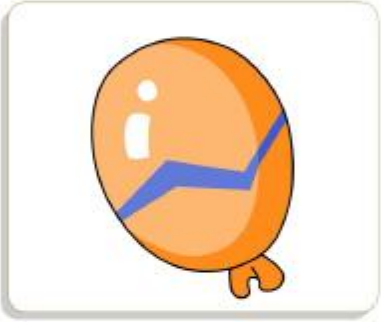

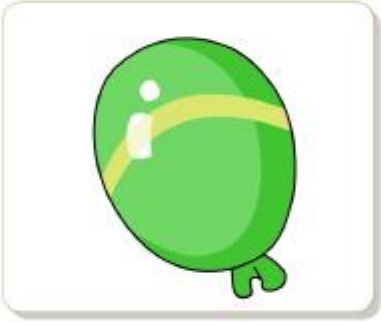

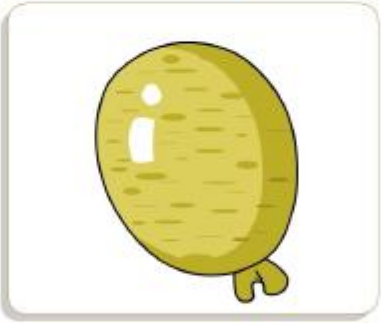

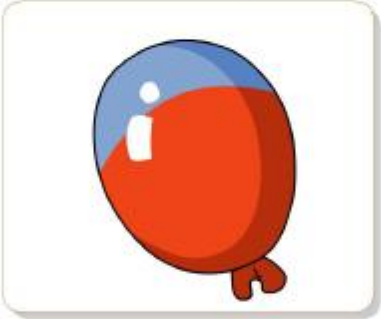

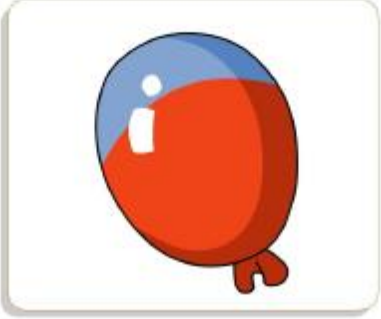

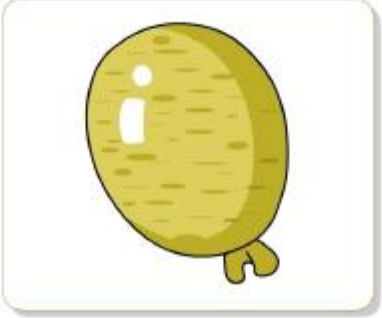

Match the balloons with the same patterns.

Paste Sticker Here

Learning Outcome: Differentiates patterns and matches identical ones

Beginning Letters

Subject: English Class: KG - I

Name: .....

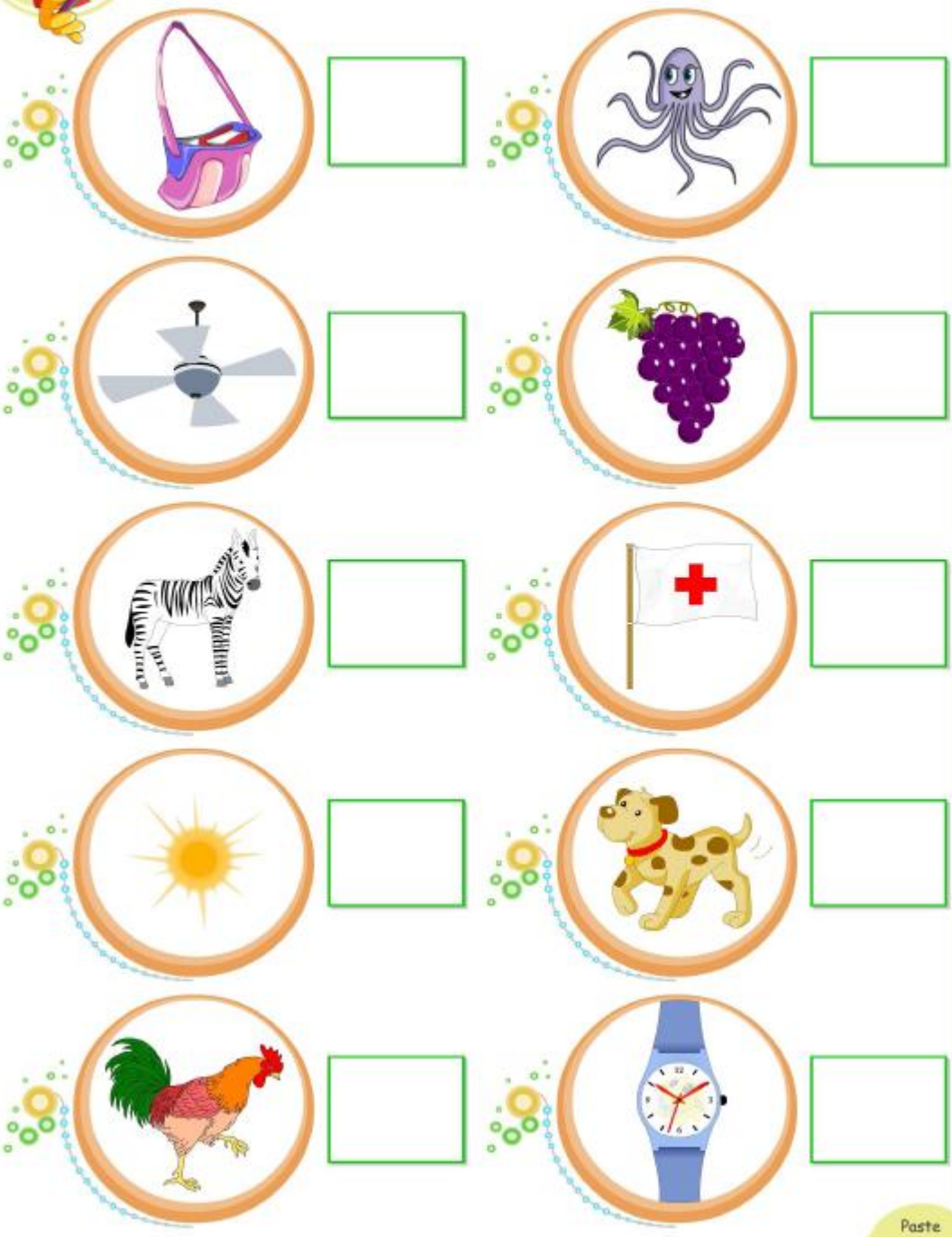

Write the beginning letter of the pictures in the space provided.

Paste Sticker Here

Learning Outcome : Recognises the names of the given pictures and identifies their beginning letters

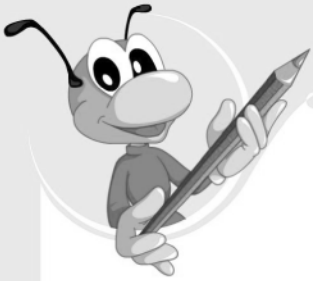

Match the Sets

Subject: Mathematics Class: KG - I

Name: .....

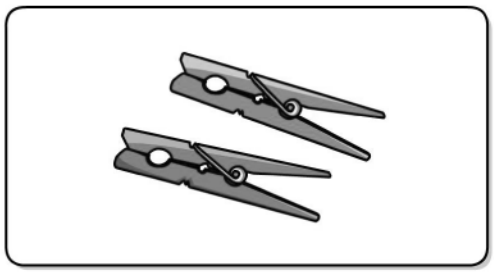

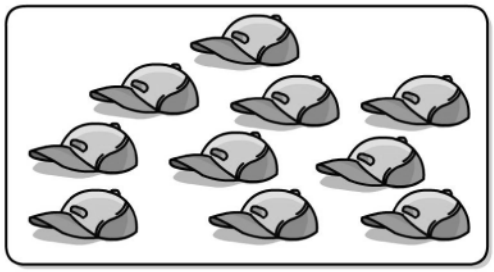

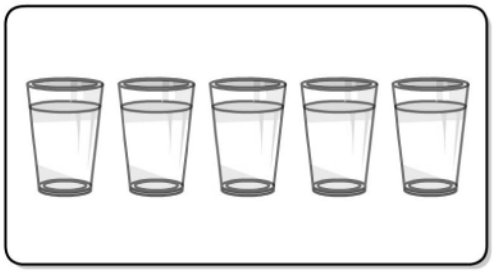

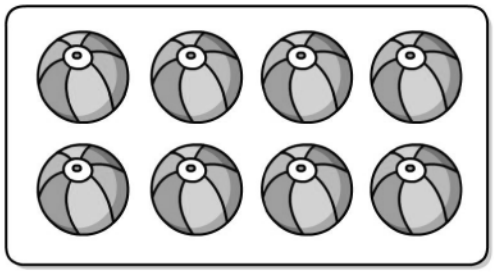

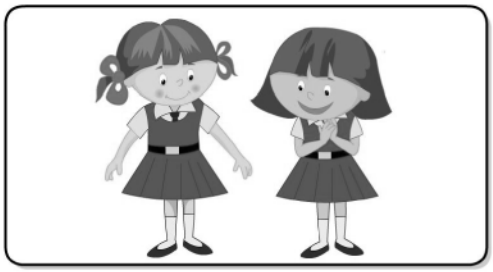

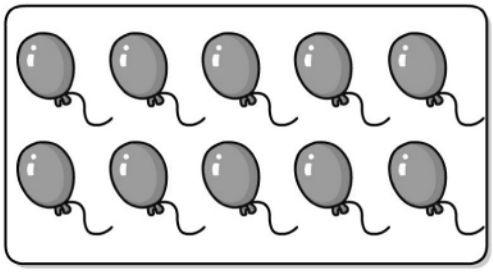

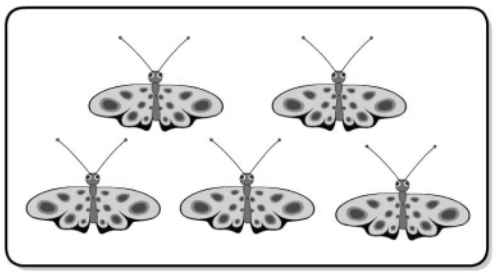

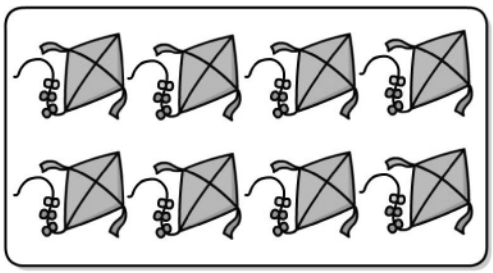

Count the number of objects in each box on the left and circle the correct number. Match each of these boxes with the box containing the same number of objects on the right.

2
3

10
9

8
9

0
6

5
6

Paste Sticker Here

Learning Outcome: Counts the given objects and recognises the number

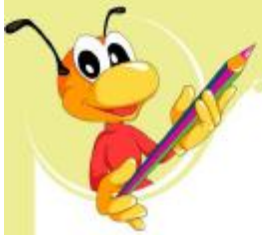

How Many?

Subject: Mathematics Class: KG - I

Name: .....

4

Count the number of the given objects and circle the correct number.

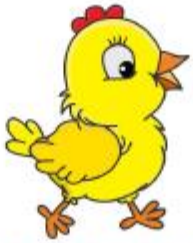

1 2

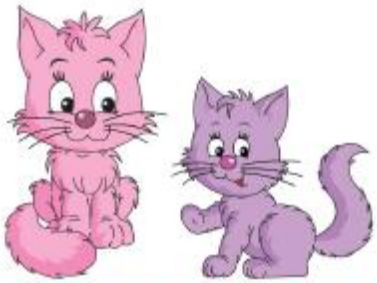

1 2

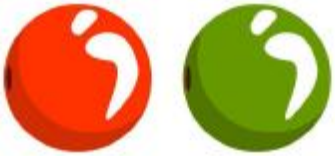

1 2

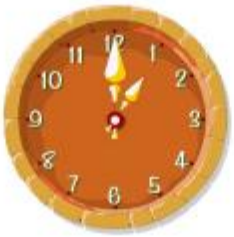

1 2

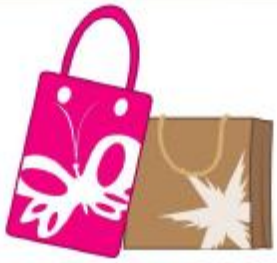

1 2

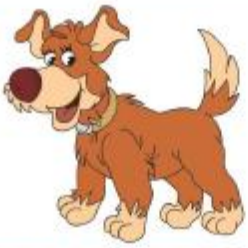

1 2

Paste Sticker Here

edurite

Learning Outcome: Counts the number of objects and recognises the correct number

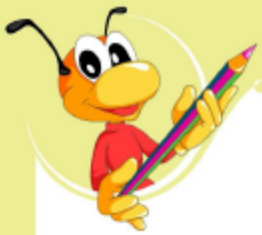

Front and Back

Subject: Mathematics Class: KG - I

Name: .....

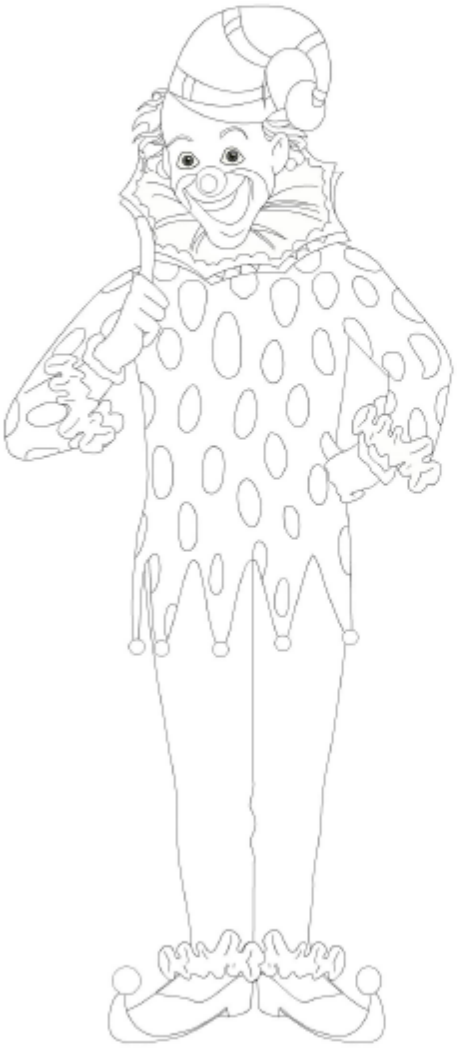

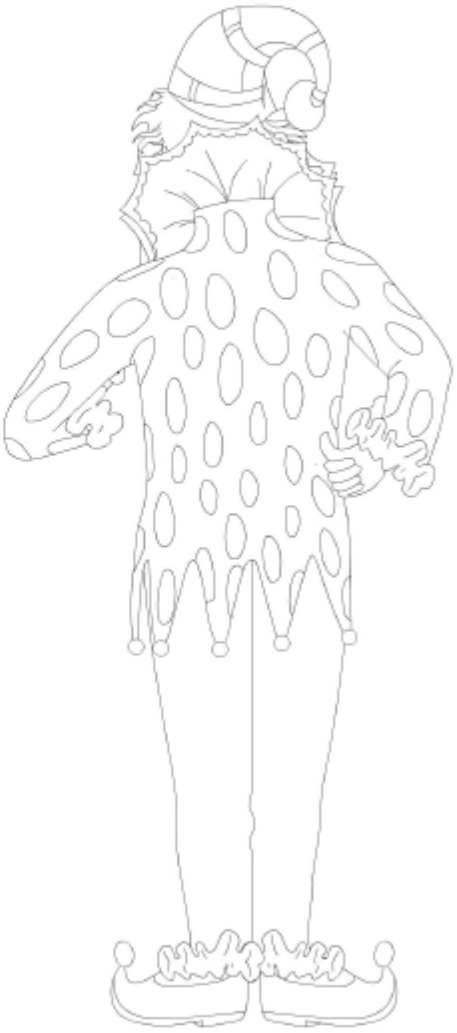

Look at the pictures of a joker. Colour his front side in red and his back side in green.

Paste Sticker Here

Learning Outcome: Distinguishes between the terms 'front' and 'back'

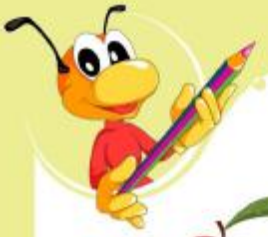

Count and Colour

Subject: Mathematics Class: KG - I

Name: .....

Colour the number box that matches with the number of the given objects.

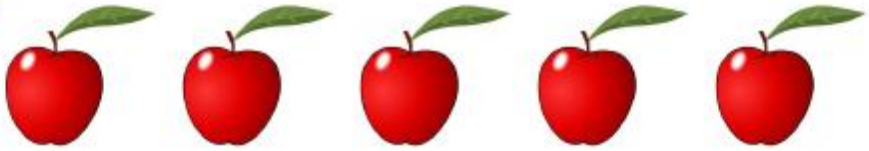

1 2 3 4 5

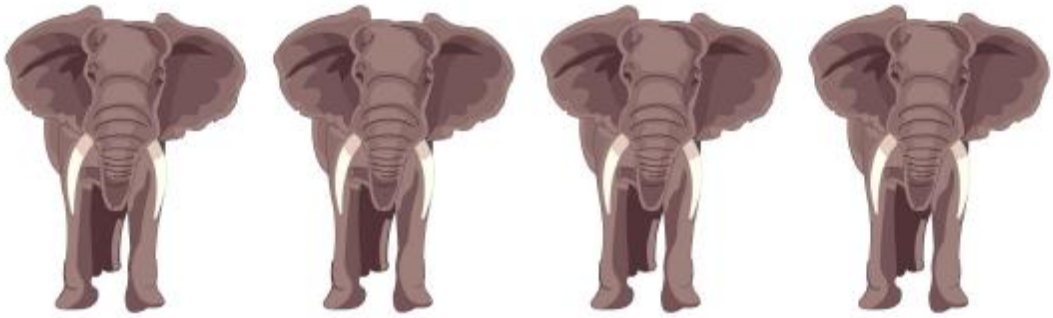

1 2 3 4 5

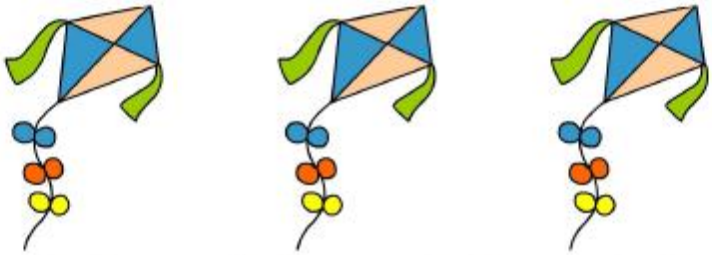

1 2 3 4 5

Paste Sticker Here

Learning Outcome: Counts the number of objects and recognises the number

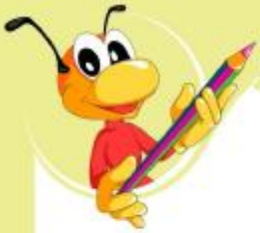

Number Sequences

Subject: Mathematics Class: KG - I

Name: .....

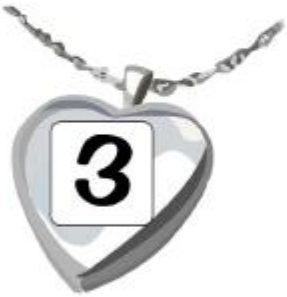

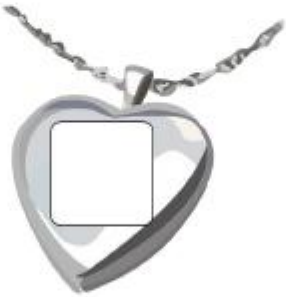

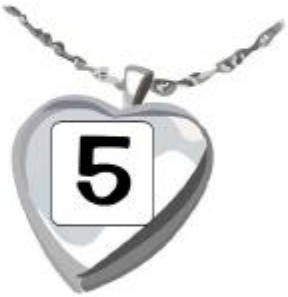

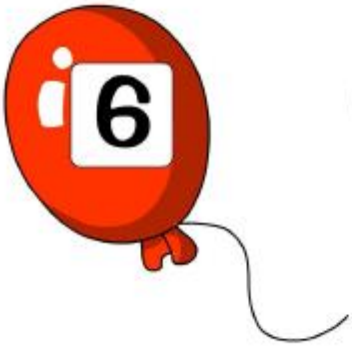

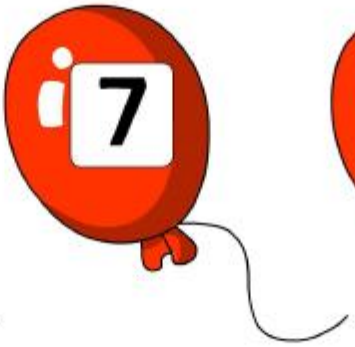

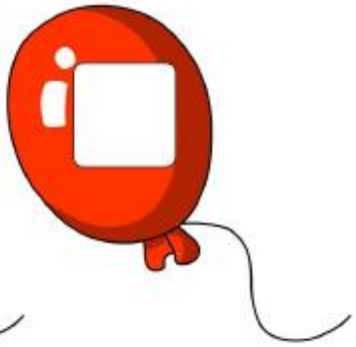

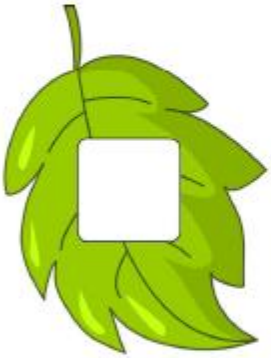

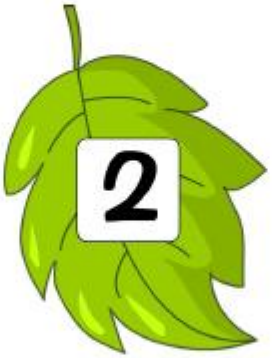

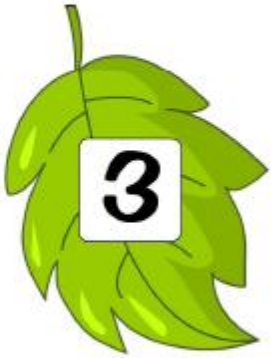

Write the missing number in each set.

Paste Sticker Here

edurite

Learning Outcome: Identifies the missing number and completes the sequence

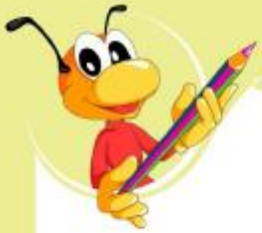

Fruit Shopping

Subject: Mathematics Class: KG - I

Name: .....

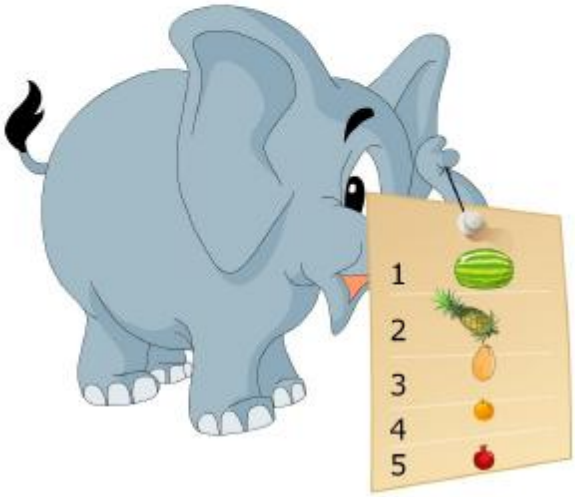

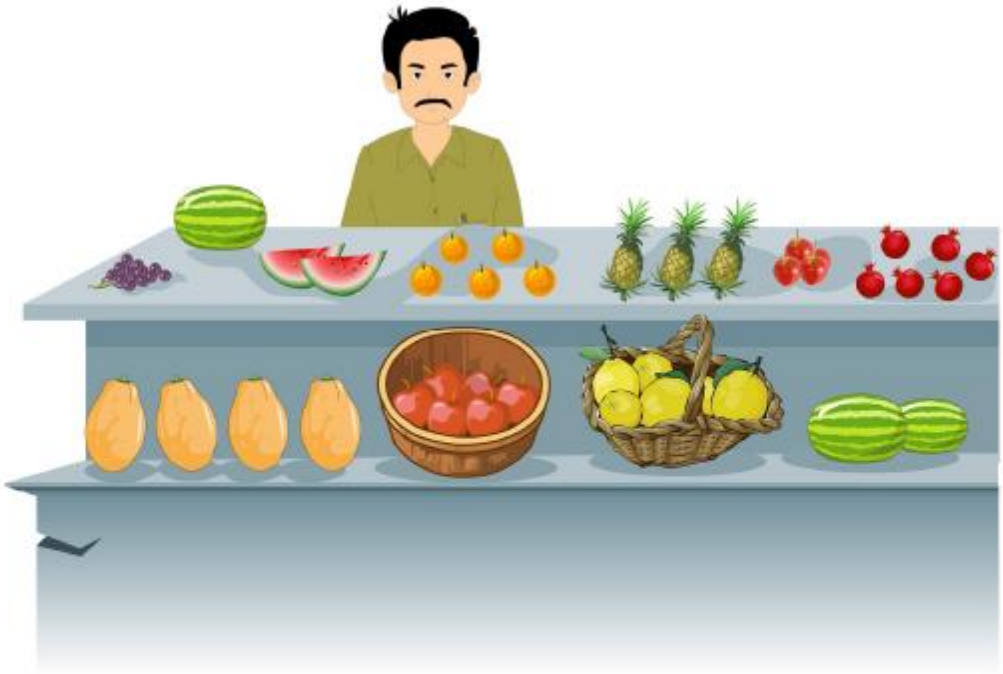

The elephant has gone to the market to buy some fruits. Read the list and circle the correct number of fruits.

Paste Sticker Here

Learning Outcome: Recognises the given numbers and quantifies them

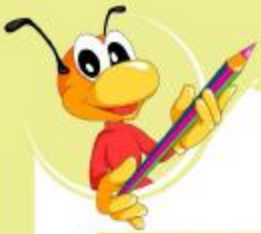

Be a Counting Master

Subject: Mathematics Class: KG - I

Name: .....

Count the number of objects in each set and circle the correct number.

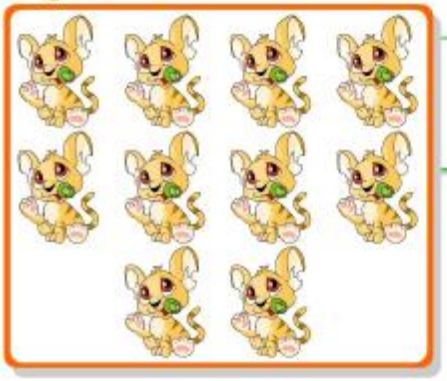

7 10 8

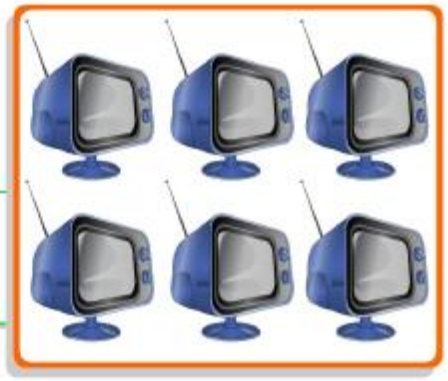

6 5 9

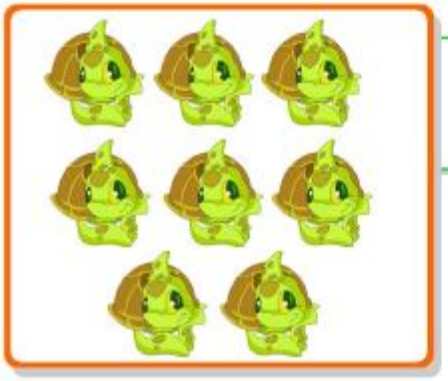

2 4 8

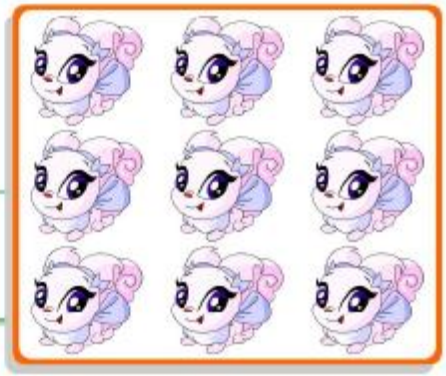

9 6 7

Paste Sticker Here

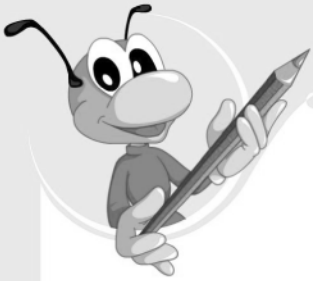

Animals and Their Young Ones

Subject: English Class: KG - II

Name: .....

Circle the young ones of the animals and name them.

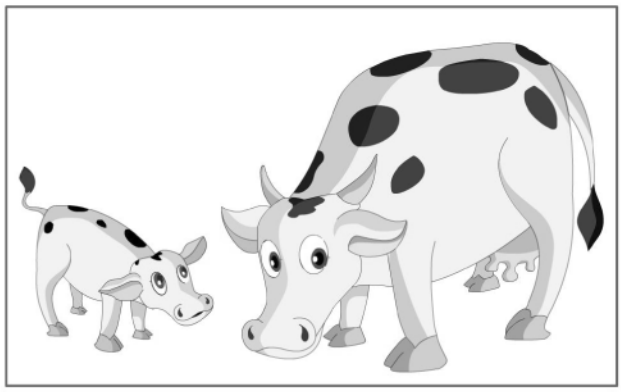

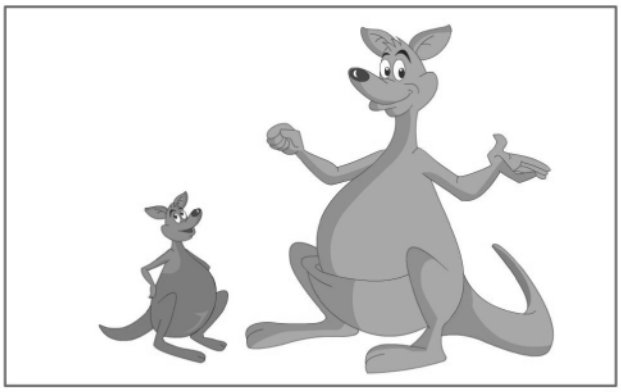

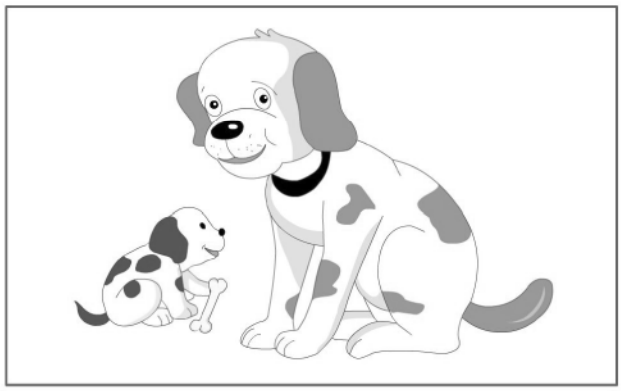

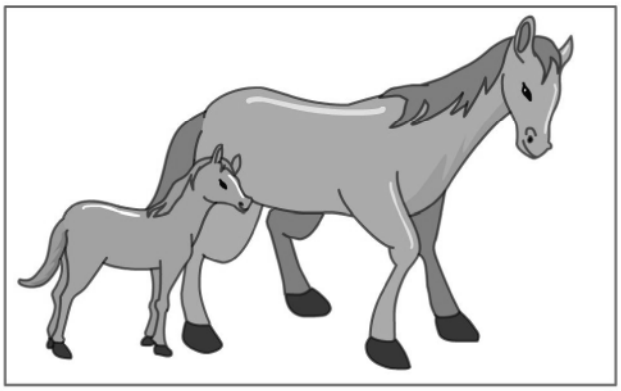

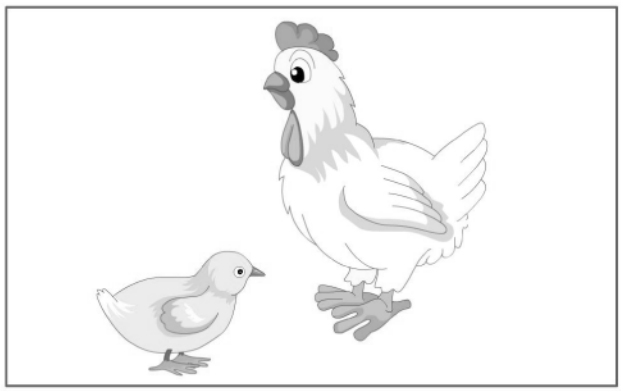

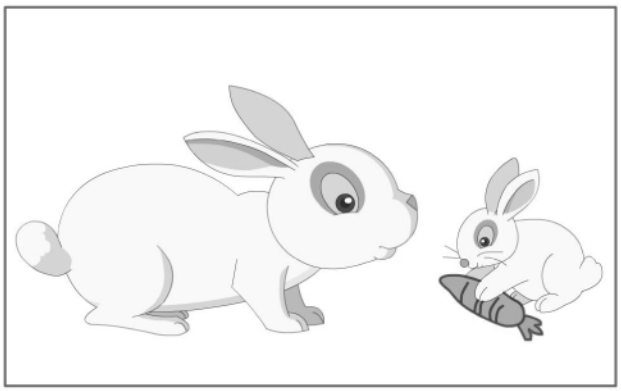

Paste Sticker Here

Learning Outcome: Recalls the names of young ones of animals and spells them

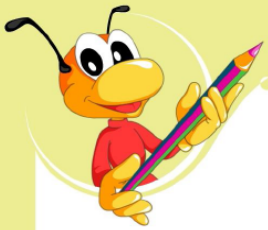

Dot to Dot

Subject: English Class: KG - II

Name: .....

1

Join the dots from 'A' to 'Z' in a sequence to find a bird, whose name ends with the 'k' sound and colour the picture. Fill in the blanks to name the bird.

The bird is a D _ c _.

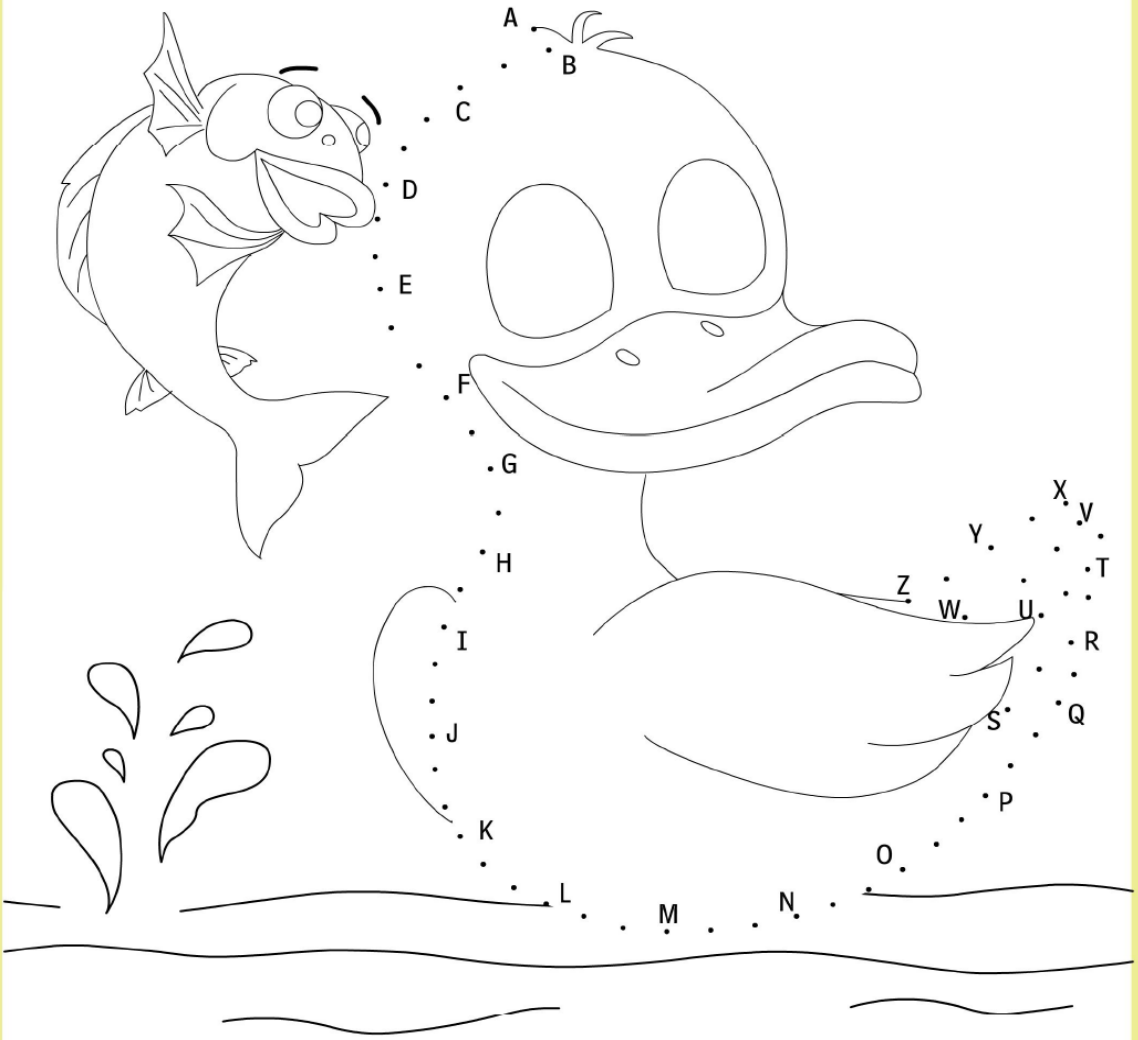

Paste Sticker Here

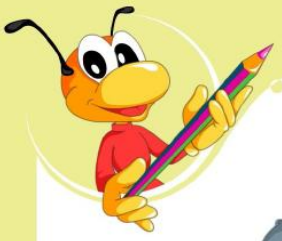

Animals and Their Habitats

Subject: English Class: KG - II

Name: .....

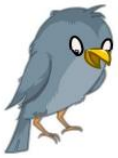

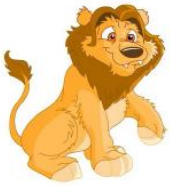

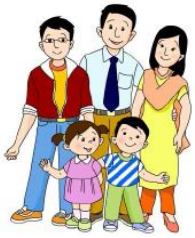

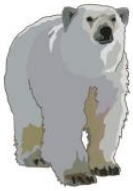

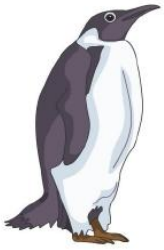

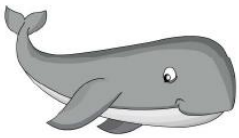

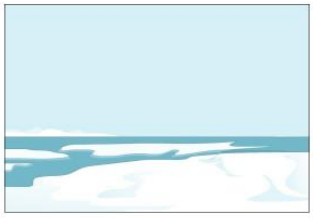

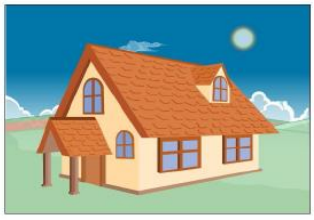

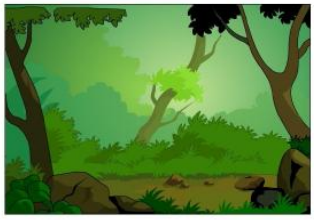

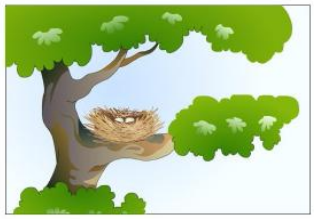

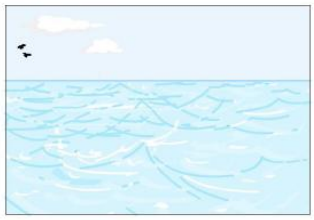

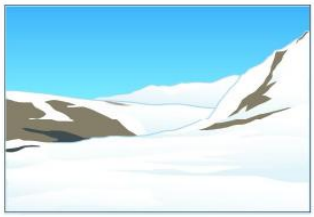

Observe the given pictures. Match the animals with their habitats by drawing lines.

Paste Sticker Here

Learning Outcome: Associates the given animals with their habitats

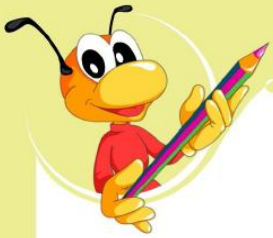

Puzzle

Subject: English Class: KG - II

Name: .....

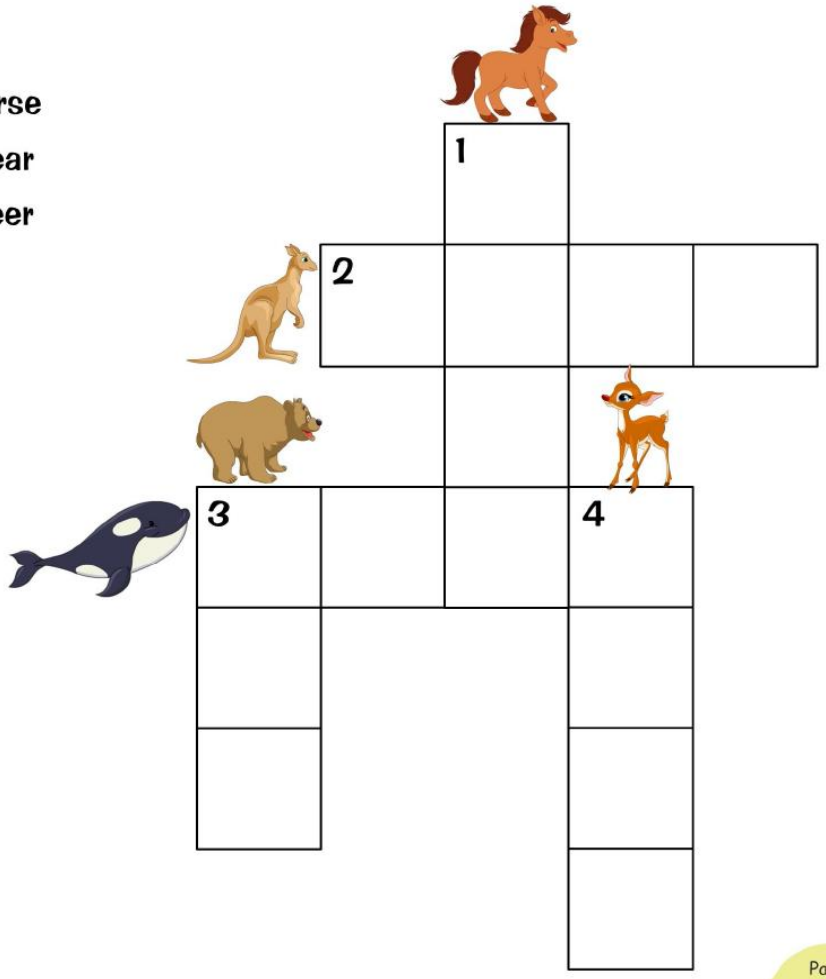

Choose a word from the word box to solve each clue. Write the answers in the puzzle.

Calf, Cub, Fawn, Foal, Joey

Across

2. Baby kangaroo
3. Baby whale

Down

1. Baby horse
3. Baby bear
4. Baby deer

Paste Sticker Here

Learning Outcome: Deciphers clues to solve the puzzle and builds vocabulary

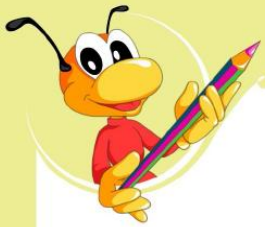

What's the letter?

Subject: English Class: KG - II

Name: .....

Say the names of the given objects aloud. Write the correct beginning letter for the given object. (One has been done for you)

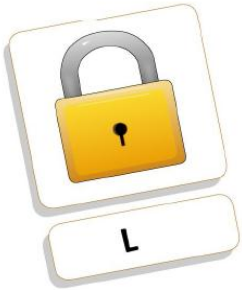

L

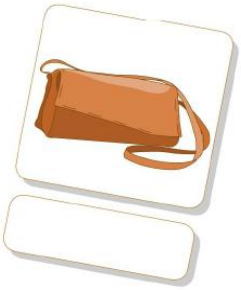

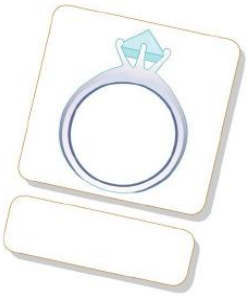

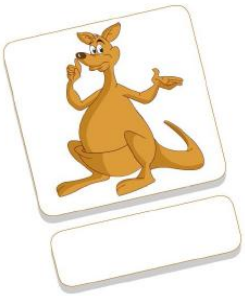

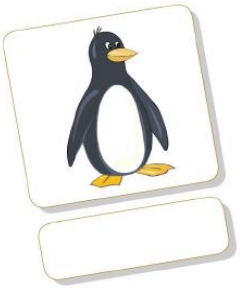

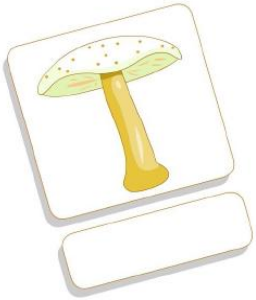

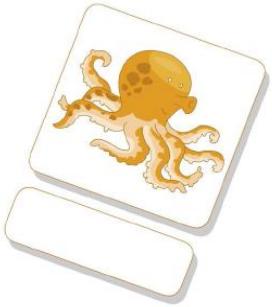

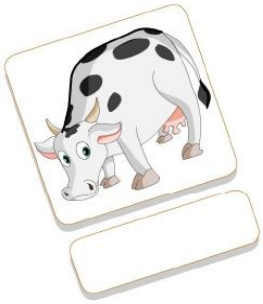

Paste Sticker Here

Maze of Clouds

Subject: English Class: KG - II

Name: .....

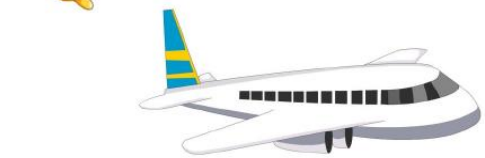

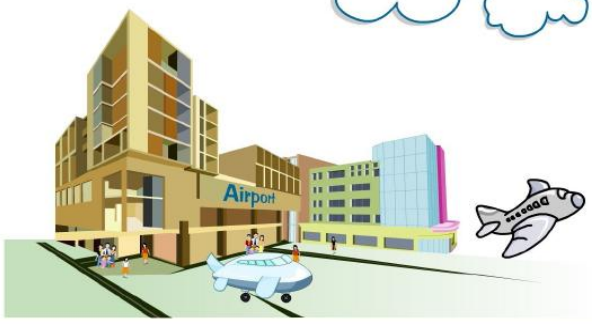

Help the aeroplane reach the airport by joining the words ending with 'll'.

hill

leg

fill

bill

gate

pill

pan

top

gill

bin

mill

nil

sill

Paste Sticker Here

Learning Outcome: Develops keen sense of observation and recognises new words

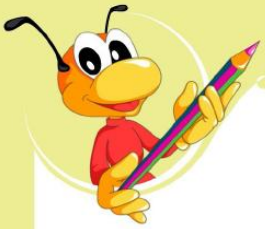

Ordering

Subject: English Class: KG - II

Name: .....

Write the names of the animals in alphabetical order.

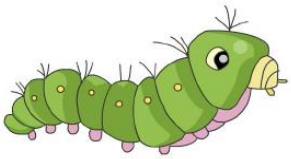

Caterpillar

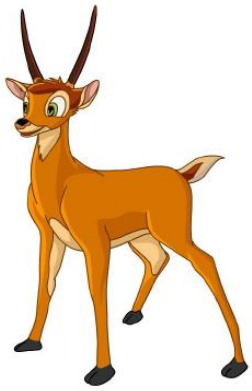

Antelope

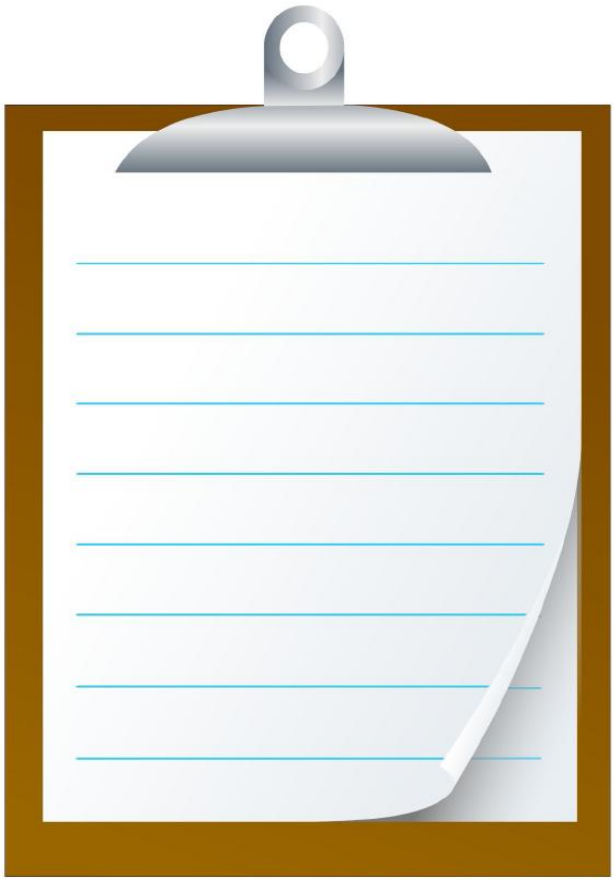

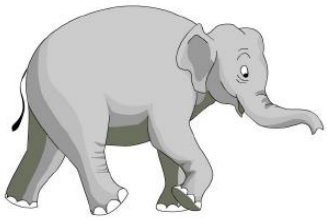

Elephant

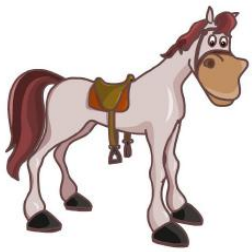

Horse

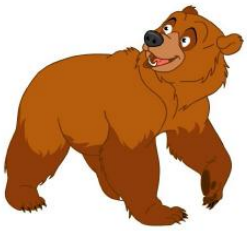

Bear

Paste Sticker Here

Learning Outcome: Recalls alphabetical order and arranges the given words accordingly

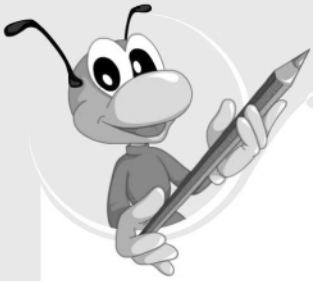

Thickest and Thinnest

Subject: Mathematics Class: KG - II

Name: .....

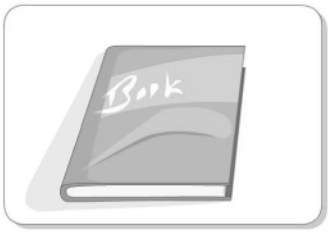

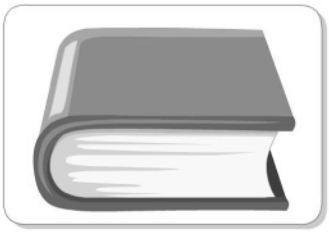

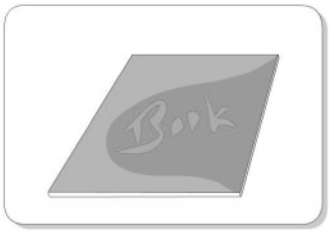

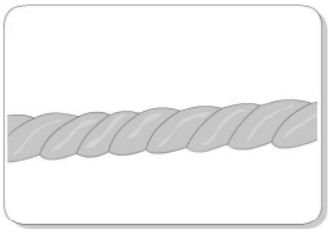

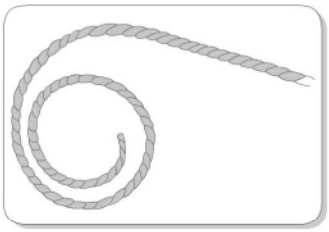

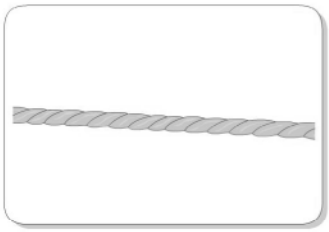

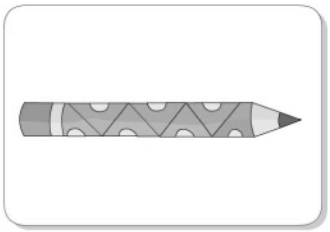

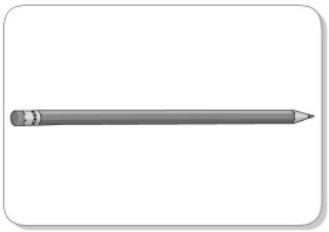

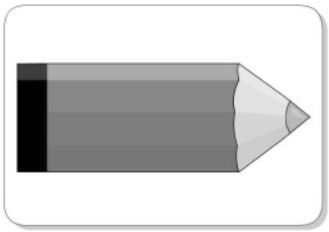

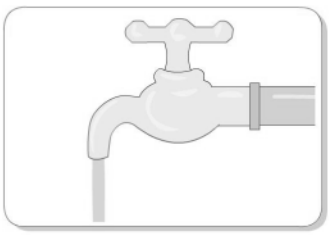

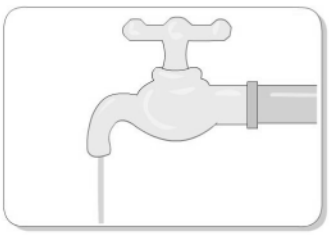

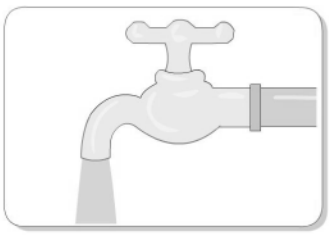

Circle the thickest object and cross out the thinnest object in each row.

Paste Sticker Here

Learning Outcome: Compares the given objects and identifies the thickest and the thinnest objects

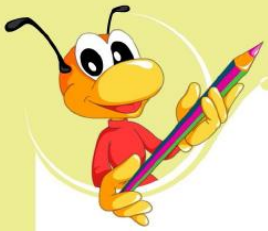

Count and Add

Subject: Mathematics Class: KG - II

Name: .....

1

Count the number of objects and write the numbers in the boxes given below. Then, add the two numbers and write the total in the box provided.

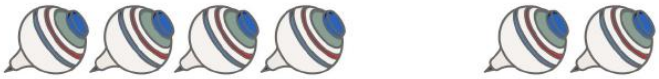

[ ] + [ ] = [ ]

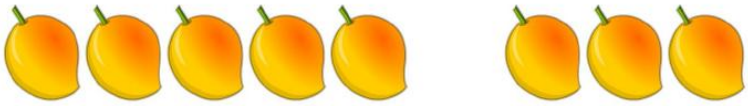

[ ] + [ ] = [ ]

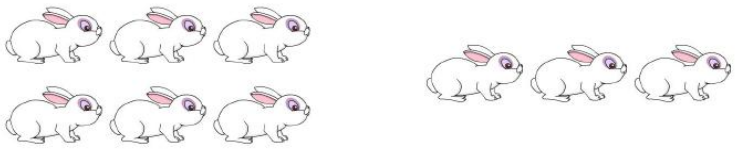

[ ] + [ ] = [ ]

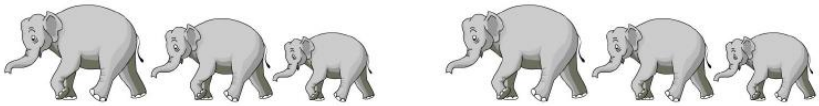

[ ] + [ ] = [ ]

Paste Sticker Here

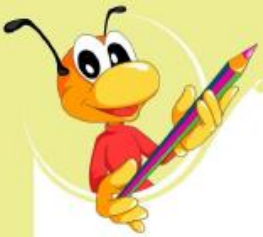

Missing Numbers

Subject: Mathematics Class: KG - II

Name: .....

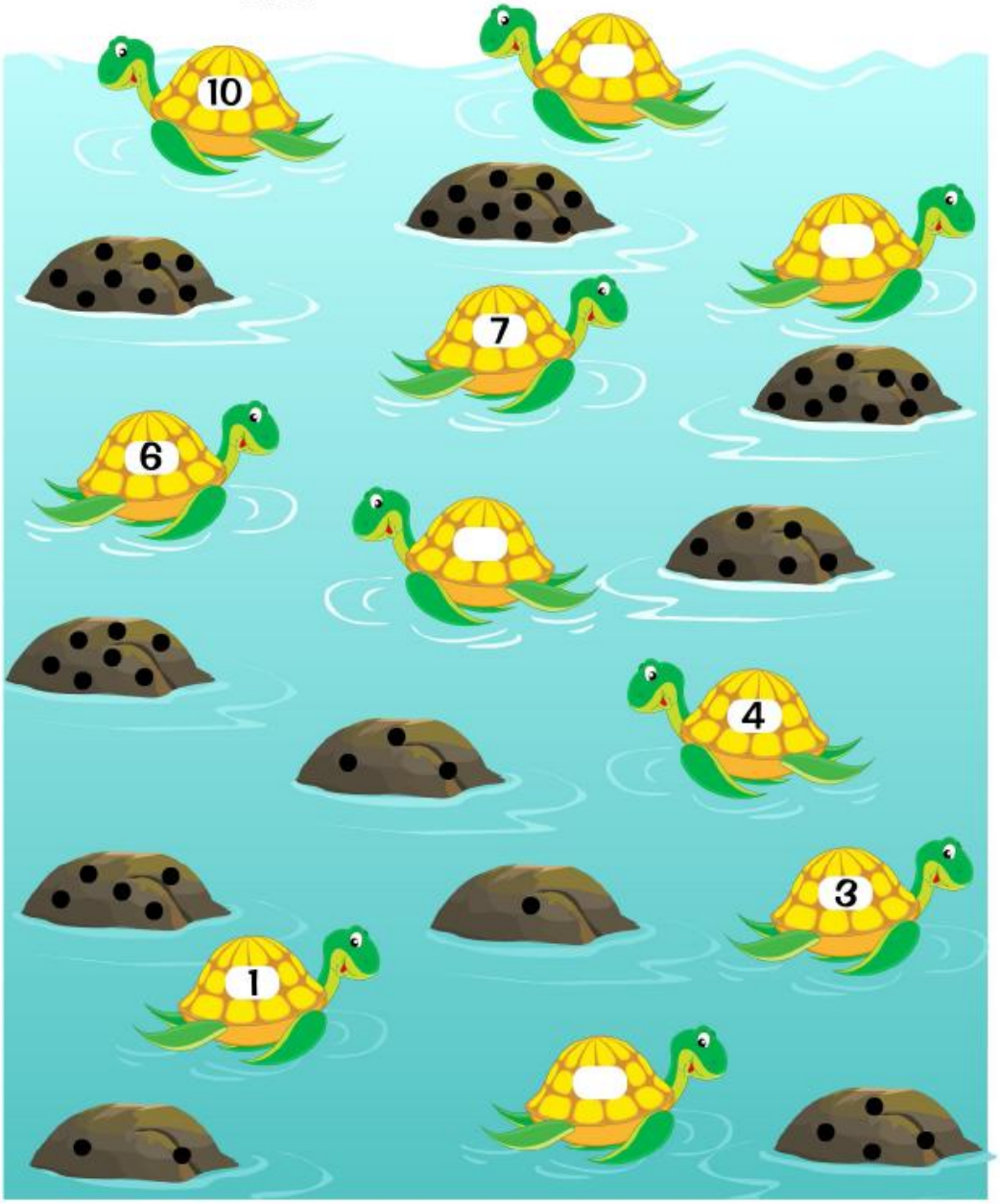

1

Complete the number sequence by writing the missing numbers on the turtle's back. Then match the numbers to the correct set of dots by drawing lines.

Paste Sticker Here

Learning Outcome: Recalls the sequence of numbers and writes accordingly

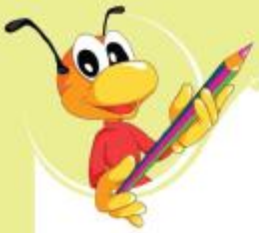

Full or Empty

Subject: Mathematics Class: KG - II

Name: .....

1

Write the time in the analog clock on the left side into the digital clock on the right side.

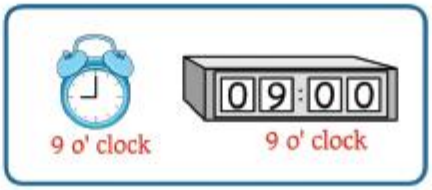

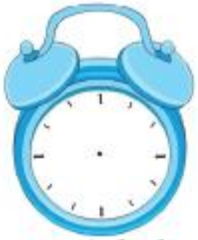

5 o' clock

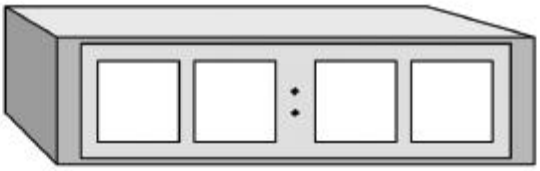

5 o' clock

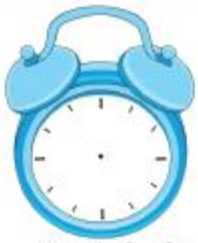

12 o' clock

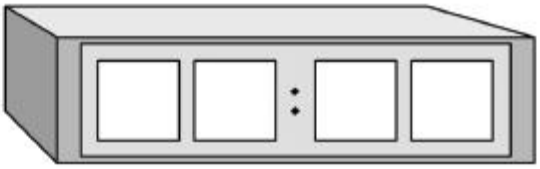

12 o' clock

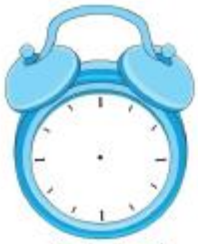

6 o' clock

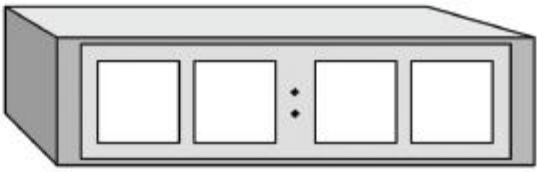

6 o' clock

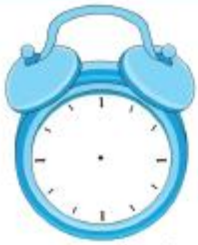

4 o' clock

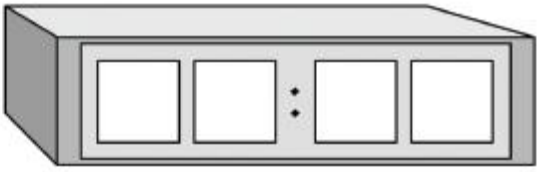

4 o' clock

Paste Sticker Here

edunte

Learning Outcome: Demonstrates the understanding of the terms 'full' and 'empty'

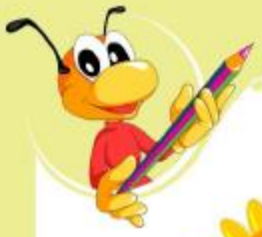

Which Number?

Subject: Mathematics Class: KG - II

Name: .....

Write the number that comes before the given number.

--- 5 --- 11

--- 9 --- 20

Write the number that comes after the given number.

25 --- 30 ---

14 --- 20 ---

Write the number that comes between the given numbers.

22 --- 24 19 --- 21

29 --- 31 48 --- 50

Paste Sticker Here

Learning Outcome: Recalls the sequence of numbers and writes accordingly

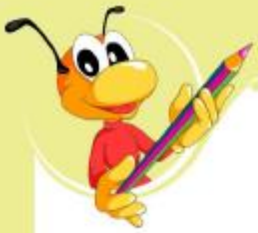

Skip Counting by 5

Subject: Mathematics Class: KG - II

Name: .....

Fill in the missing numbers in a sequence. Draw the flowers and colour them. Read aloud the numbers in the flowers to understand skip counting by 5.

1 2 3 4 5 6 7 8 9 10

11 12 13 14 15 20

Paste Sticker Here

Learning Outcome: Recalls the sequence of numbers from 1 to 100 and comprehends the concept of skip counting by 5

What's the Engine Number?

Subject: Mathematics Class: KG - II

Name: .....

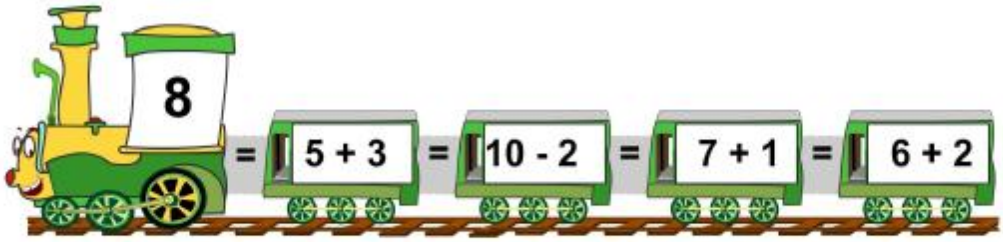

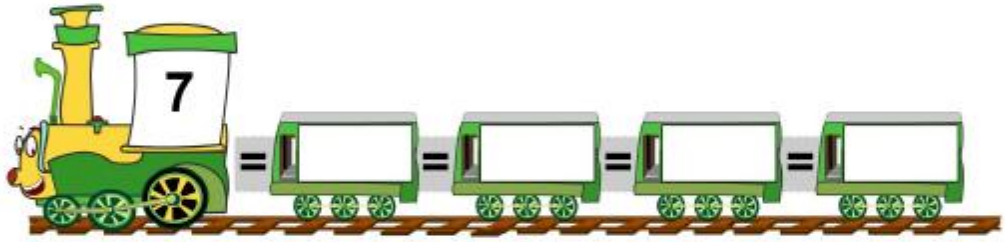

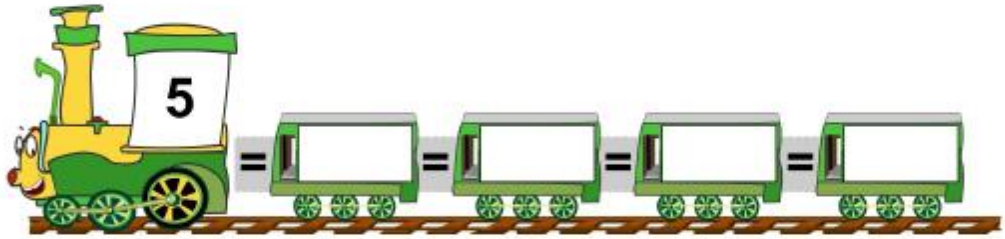

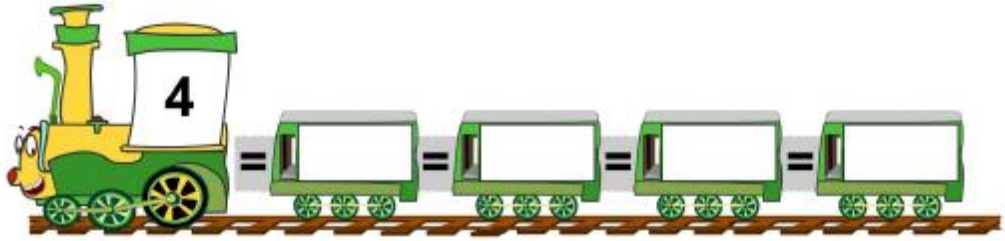

5

Write addition and subtraction facts for each number. (One has been done for you)

Paste Sticker Here

edurite

Learning Outcome: Applies the concept of addition and subtraction to arrive at the desired result