Laboratory Exercise 6

Finite State Machines
October 25, 2016

Learning Objectives

The purpose of this lab is to learn how to create FSMs as well as use them to control a datapath over multiple clock cycles.

Preparation Before the Lab

You are required to complete Parts I to III of the lab by writing and testing Verilog code and compiling it with Quartus. Show your relevant preparation (schematics, Verilog, and simulations) for Parts I to III to the teaching assistants. You must simulate your circuit with ModelSim (using reasonable test vectors you can justify). You should also show state diagrams for Parts II and III.

In-lab Work

You are required to implement and test all of Parts I to III of the lab. You need to demonstrate them to the teaching assistants.

Part I

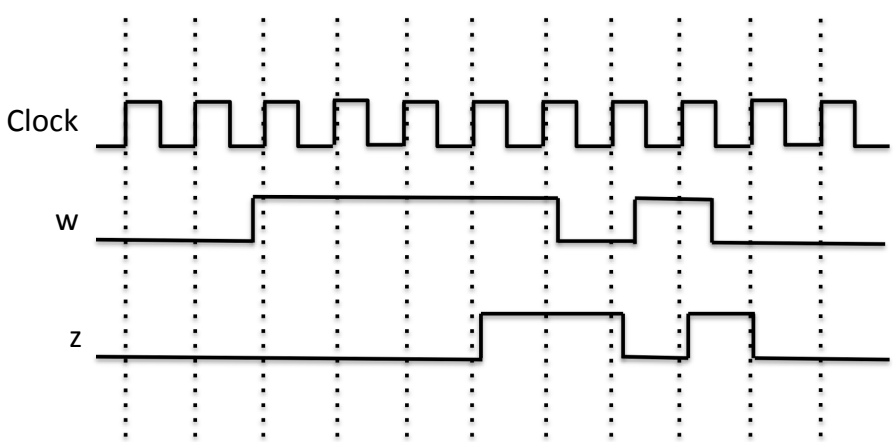

Figure 1: Required timing for the output z.

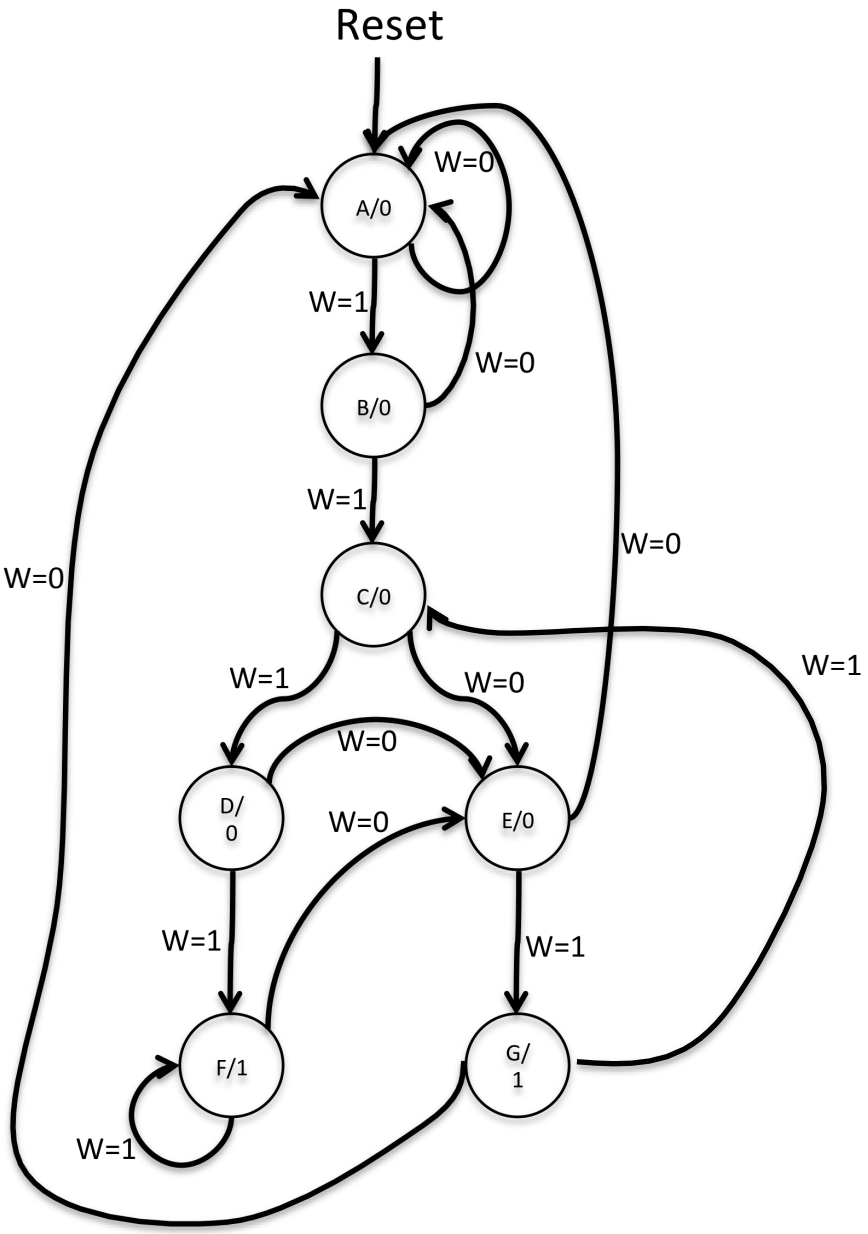

Figure 2: A state diagram for the FSM.

We wish to implement a finite state machine (FSM) that recognizes two specific sequences of applied input symbols, namely four consecutive 1s or the sequence 1101. There is an input w and an output z. Whenever $w = 1$ for four consecutive clock pulses, or when the sequence 1101 appears on w across four consecutive clock pulses, the value of z has to be 1; otherwise, $z = 0$. Overlapping sequences are allowed, so that if $w = 1$ for five consecutive clock pulses the output z will be equal to 1 after the fourth and fifth pulses. Figure 1 illustrates the required relationship between w and z. A state diagram for this FSM is shown in Figure 2.

Figure 3 shows a partial Verilog file for the required state machine. Study and understand this code as it provides a model for how to clearly describe a finite state machine that will both simulate and synthesize properly.

The toggle switch SW_0 on the DE1-SoC board is an active-low synchronous reset input for the FSM, SW_1 is the w input, and the pushbutton KEY_0 is the clock input that is applied manually. The LED $LEDR_9$ is the output z, and the state flip-flop outputs are assigned to $LEDR_{3-0}$.

```
//SW[0] reset when 0
//SW[1] input signal

//KEY[0] clock signal

//LEDR[3:0] displays current state
//LEDR[9] displays output

module sequence_detector(SW, KEY, LEDR);
    input [9:0] SW;
    input [3:0] KEY;
    output [9:0] LEDR;

    wire w, clock, reset_b;

    reg [3:0] y_Q, Y_D; // y_Q represents current state, Y_D represents next state
    wire out_light;

    parameter A = 4'b0000, B = 4'b0001, C = 4'b0010, D = 4'b0011, E = 4'b0100, F = 4'b0101, G = 4'b0110;

    assign w = SW[1];
    assign clock = ~KEY[0];
    assign reset_b = SW[0];

   // State table
   // The state table should only contain the logic for state transitions
   // Do not mix in any output logic.  The output logic should be handled separately.
   // This will make it easier to read, modify and debug the code.

   always @(*)
     begin: state_table
        case (y_Q)
            A: begin
                   if (!w) Y_D = A;
                   else Y_D = B;
               end
            B: begin
                   if(!w) Y_D = A;
                   else Y_D = C;
               end
            C: ???
            D: ???
            E: ???
            F: ???
            G: ???
            default: Y_D = A;
        endcase
    end // state_table


   // State Registers

    always @(posedge clock)
    begin: state_FFs
        if(reset_b == 1'b0)
            y_Q <= 4'b0000;
        else
            y_Q <= Y_D;
    end // state_FFS


   // Output logic
   // Set out_light to 1 to turn on LED when in relevant states

   assign out_light = ((y_Q == ???) | (y_Q == ???));

   // Connect to I/O

    assign LEDR[9] = out_light;
    assign LEDR[3:0] = y_Q;
endmodule
```

Figure 3: Verilog code for the FSM.

Perform the following steps:

1. Begin with the template code provided online `sequence_detector.v`. **(PRELAB)**
2. Complete the state table and the output logic. **(PRELAB)**
3. Simulate your circuit with ModelSim for a variety of input settings, ensuring the output waveforms are correct. **(PRELAB)**
4. Compile the project. **(PRELAB)**
5. Download the compiled circuit into the FPGA. Test the functionality of the circuit on your board.

Part II

Most non-trivial digital circuits can be separated into two main functions. One is the *datapath* where the data flows and the other is the *control path* that manipulates the signals in the datapath to control the operations performed and how the data flows through the datapath. In previous labs, you learned how to construct a simple ALU, which is a common datapath component. In Part I of this lab you have already constructed a simple *finite state machine* (FSM), which is the most common component used to implement a control path. Now you will see how to implement an FSM to control a datapath so that a useful operation is performed. This is an important step towards building a microprocessor as well as any other computing circuit.

In this part, you are given a datapath and also an FSM that controls this datapath and performs $A^2 + C$. Observe that the example code loads all four values, despite using only two of the values in the computed result. This will give you a head start on the next part. Also, often when you inherit code, there might be parts of it that may not be used or be relevant because of how the code evolved. It is up to you to figure out what is relevant for the task you are given. Feel free to modify the code you are given, if you feel it is necessary to achieve the final result required.

Using the given datapath, you are required to implement an FSM that controls it to perform the computation:

$$Ax^2 + Bx + C$$

The values of x, A, B and C will be preloaded by the user on the switches before the computation begins.

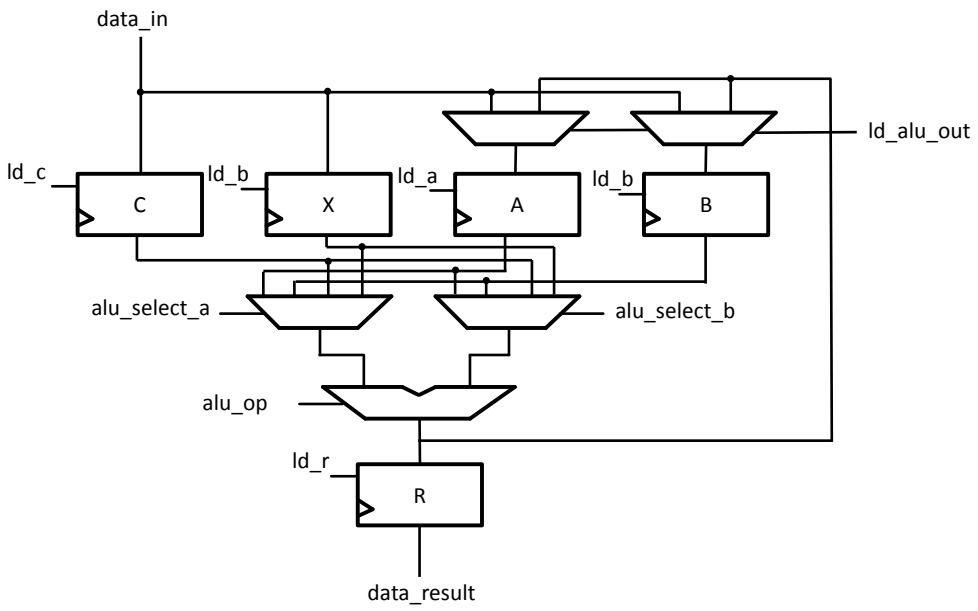

Figure 4: Block diagram of datapath.

Figure 4 shows the block diagram of the datapath you will build. Resets are not shown, but do not forget them. The datapath will carry 8-bit unsigned values. Assume that the input values are small enough to not cause any overflows at any point in the computation, i.e., no results will exceed $2^8 - 1 = 255$. The ALU needs only to perform addition and multiplication, but you could use a variation of the ALU you built previously to have more operations available for solving other equations if you wish to try some things on your own. There are four registers R_x, R_A, R_B and R_C used at the start to store the values of x, A, B and C, respectively. The registers R_A and R_B can be overwritten during the computation. There is one output register, R_R, that captures the output of the ALU and displays the value in binary on the LEDs and in hex on the HEX displays. Two 8-bit-wide, 4-to-1 multiplexers at the inputs to the ALU are used to select which register values are input to the ALU.

All registers have enable signals to determine when they are to load new values and an active low synchronous reset.

The provided circuit operates in the following manner. After an active low synchronous reset on *KEY*$_0$, you will input the value for R_A on switches $SW[7:0]$. When *KEY*$_1$ is pushed and released, R_A will be loaded and then you will input the next value on the switches that will be loaded into R_B. Likewise for R_C and R_X. Computation will start after *KEY*$_1$ is pressed and released for loading R_X. When computation is finished, the final result will be loaded into R_R. This final result should be displayed on *LEDR*$_{7-0}$ in binary and *HEX0* and *HEX1* in hex. You will use *CLOCK_50* as your clock.

Perform the following steps:

1. Examine the provided Verilog code. This is a major step in this part of the lab. You will not need to write much Verilog, but you'll need to fully understand the provided Verilog to make your modifications. **(PRELAB)**

2. Determine a sequence of steps similar to the datapath example shown in lecture that controls your datapath. You should draw a table that shows the state of the Registers and control signals for each cycle of your computation. **(PRELAB)**

3. Draw a state diagram for your controller starting with the register load states provided in the example FSM. **(PRELAB)**

4. Modify the provided FSM to implement your controller and synthesize it. You should only need to modify the control module. **(PRELAB)**

5. To examine the circuit produced by Quartus open the RTL Viewer tool (Tools > Netlist Viewers > RTL Viewer). Find (on the left panel) and double-click on the box shown in the circuit that represents the finite state machine, and determine whether the state diagram that it shows properly corresponds to the one you have drawn. To see the state codes used for your FSM, open the Compilation Report, select the Analysis and Synthesis section of the report, and click on State Machines.

   The state codes after synthesis may be different from what you originally specified. This is because the tool may have found a way to optimize the logic better by choosing a different state assignment. If you really need to use your original state assignment, there is a setting to keep it. **(PRELAB)**

6. Simulate your circuit with ModelSim for a variety of input settings, ensuring the output waveforms are correct. It is recommended that you start by simulating the datapath and controller modules separately. Only when you are satisfied that they are working individually should you combine them into the full design. Why is this approach better? (Hint: Consider the case when your design has 20 different modules.) **(PRELAB)**

7. After you are satisfied with your simulations, download and test the functionality of the circuit on the FPGA board.

Part III

Division in hardware is the most complex of the four basic operations. Add, subtract and multiply are much easier to build in hardware. For this part, you will be designing a 4-bit restoring divider using a finite state machine.

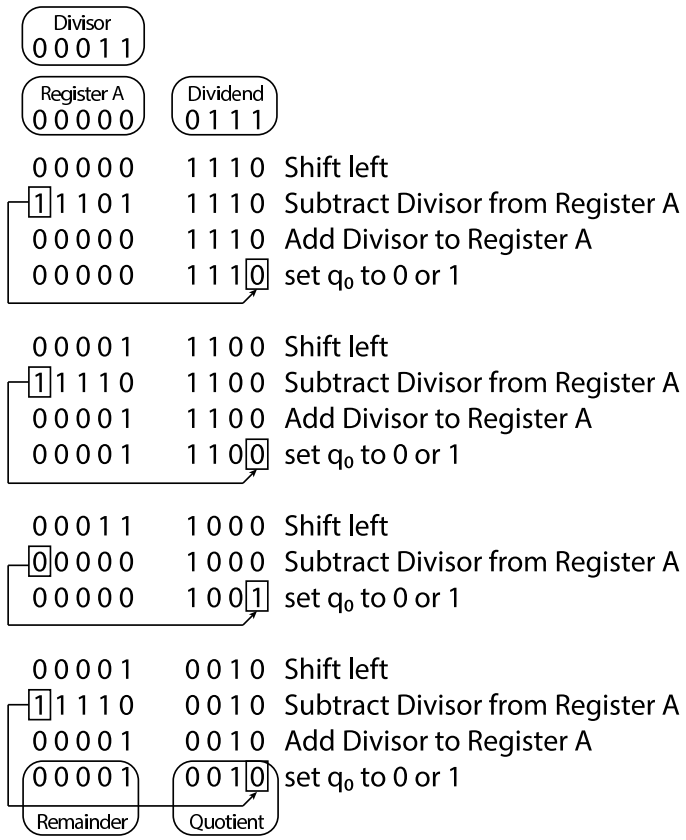

Figure 5: An example showing how the restoring divider works.

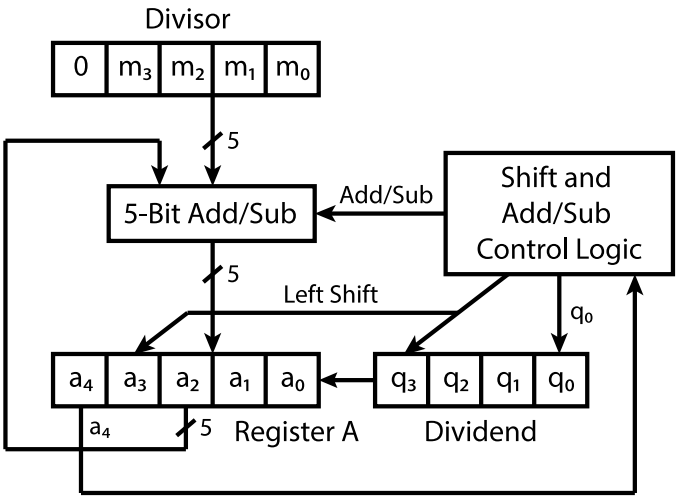

Figure 6: Block diagram of restoring divider.

Figure 5 shows an example of how the restoring divider works. This mimics what you do when you do long division by hand. In this specific example, number 7 (*Dividend*) is divided by number 3 (*Divisor*). The restoring divider starts with *Register A* set to *0*. The *Dividend* is shifted left and the bit shifted out of the left most bit of the *Dividend* (called the most significant bit or MSB) is shifted into the least significant bit (LSB) of *Register A* as shown in Figure 6.

The *Divisor* is then subtracted from *Register A*. If the MSB of *Register A* is a *1*, then we restore *Register A* back to its original value by adding the *Divisor* back to *Register A*, and set the LSB of the *Dividend* to *0*. Else, we do not perform the restoring addition and immediately set the LSB of the *Dividend* to *1*. You may use the subtract $(-)$ and addition $(+)$ operators in Verilog to perform the subtraction and addition. As you will see in later lectures, the *1* in the MSB of *Register A* means that the value in *Register A* after the subtraction is a negative number, meaning that the *Divisor* is larger than the original value in *Register A*. That is why *Register A* is *restored* by adding back the *Divisor*.

This cycle is performed until all the bits of the *Dividend* have been shifted out. Once the process is complete, the new value of the *Dividend* register is the *Quotient*, and *Register A* will hold the value of the *Remainder*.

To implement this part, you will use SW_{3-0} for the divisor value and SW_{7-4} for the dividend value. Use *CLOCK_50* to for the clock signal, KEY_0 as a synchronous active high reset, and KEY_1 as the *Go* signal to start computation. The output of the *Divisor* will be displayed on *HEX0*, the *Dividend* will be displayed on *HEX2*, the *Quotient* on *HEX4*, and the *Remainder* on *HEX5*. Set the remaining HEX displays to *0*. Also display the *Quotient* on *LEDR*.

Structure your code in the same way as you were shown in Part II.

Perform the following steps.

1. Draw a schematic for the datapath of your circuit. It will be similar to Figure 6. You should show how you will initialize the registers, where the outputs are taken, and include all the control signals that you require. **(PRELAB)**
2. Draw the state diagram to control your datapath. **(PRELAB)**
3. Draw the schematic for your controller module. **(PRELAB)**
4. Draw the top-level schematic showing how the datapath and controller are connected as well as the inputs and outputs to your top-level circuit. **(PRELAB)**
5. Write the Verilog code that realizes your circuit. **(PRELAB)**
6. Simulate your circuit with ModelSim for a variety of input settings, ensuring the output waveforms are correct. **(PRELAB)**
7. After you are satisfied with your simulations, download and test the functionality of the circuit on the FPGA board.