Lembar kerja

Volume

Jumlah questions: 10

Estimasi pengerjaan: 10menit

Nama instruktur: piya anggraini

Nama

Kelas

Tanggal

1. When you are finding the length x width of a 3-dimensional figure, this is also called the:

   a) base
   b) perimeter
   c) volume
   d) width

2. Joy wants to create a box with a volume of 8 cubic units. Which dimensions would work?

   a) length: 2 units
      width 4 units
      height: 3 units
   b) length: 2 units
      width: 4 units
      height: 1 unit
   c) length: 8 units
      width: 8 units
      height: 8 units
   d) length: 4 units
      width: 2 units
      height: 2 units

3. 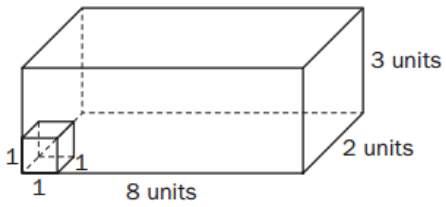

   Find the volume of the rectangular prism. How many unit cubes would it take to make the rectangular prism?

   a) 48 cubic units
   b) 24 cubic units
   c) 13 cubic units
   d) 13 square units

4.

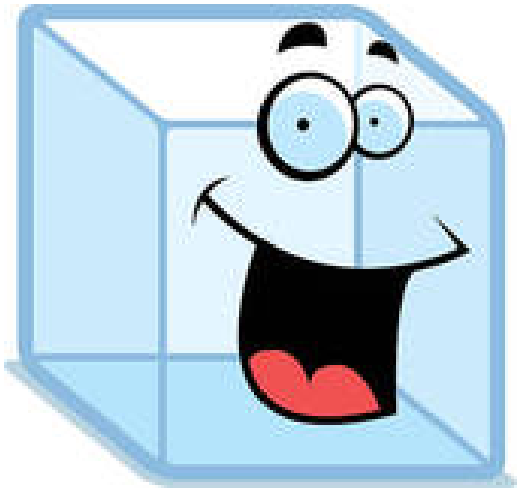

Each side of this ice cube measures 2 inches. What is the volume of the ice cube?

a) 8 cubic inches

b) 8 square inches

c) 12 cubic inches

d) 6 cubic inches

5.

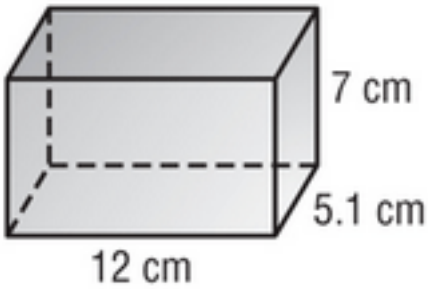

Find the Volume

a) 428.4 cm^3

b) 412.8 cm^3

c) 400 cm^3

d) 404.2 cm^3

6.

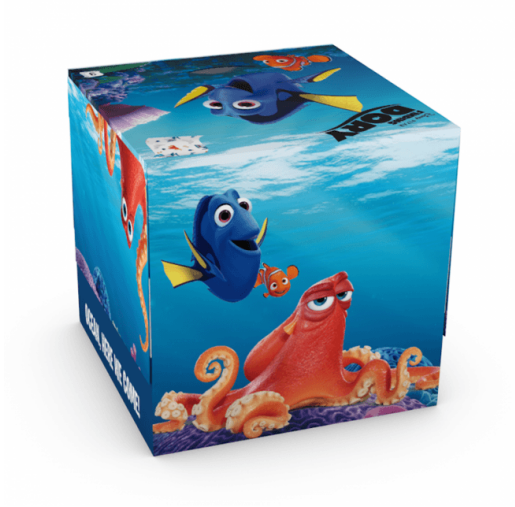

Mrs. Coury has a Finding Dory tissue box on her desk. The box has a base of 8.4 in^2 and a height of 5 inches. what is the volume of the tissue box in cubic inches?

a) 45 in^3

b) 42 in^3

c) 40.20 in^3

d) 42.1 in^3

7.

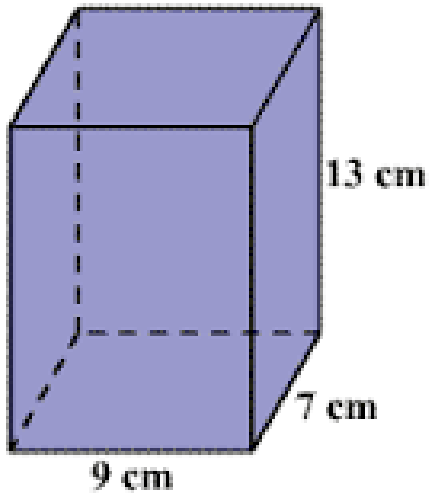

Find the volume of the figure.

a) 91 cm^3

b) 409.5 cm^3

c) 63 cm^3

d) 819 cm^3

8.

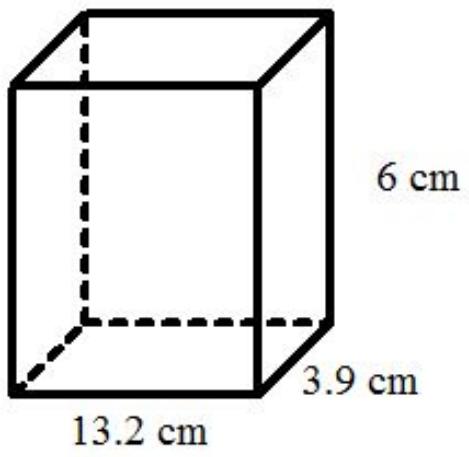

Find the volume of the given figure.

a) 3088.8 cm^3

b) 302.9 cm^3

c) 308.88 cm^3

d) 312.8 cm^3

9.

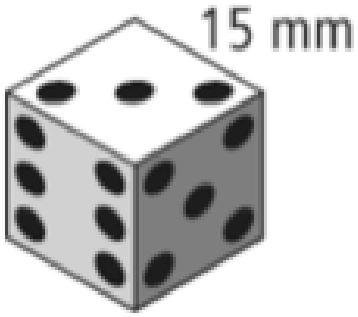

Find the volume.

a) 45mm^3

b) 3,375mm^3

c) 45mm^2

d) 3,375mm^2

10. If a rectangular prism's volume is 420cm^3. The prism has a length of 12cm, and width of 7cm, what is height of the rectangular prism?

a) 420cm

b) 12cm

c) 5cm

d) 84cm

Kunci Jawaban

1. a) base
2. b) length: 2 units
   width: 4 units
   height: 1 unit
3. a) 48 cubic units
4. a) 8 cubic inches
5. a) 428.4 cm^3
6. b) 42 in^3
7. d) 819 cm^3
8. c) 308.88 cm^3
9. b) 3,375mm^3
10. c) 5cm