



STRENGTH
☐ ____ Saving Throw




DEXTERITY
☐ ____ Saving Throw




CONSTITUTION
☐ ____ Saving Throw


A diagram of a speedometer scale. The scale is represented by a horizontal line with a dashed line above it. The word "SPEED" is written above the dashed line. Below the scale, there are two rectangular boxes. The left box is labeled "Flying" and the right box is labeled "Turning".

HIT DICE MAXIMUM _____





HIT DICE SPENT

Successes


DESTRUCTION SAVES

[illegible]

NAVCOMPUTER BONUS

[illegible][illegible]

[illegible]

[illegible]