THE UNIVERSITY of ADELAIDE

**Mock Examination Do Not Use!**

| | |
|---|---|
| **001956 / 102691** | **Computer Systems - UG / PG**<br>**COMP SCI 2000 / 7081** |

| | |
|---|---|
| Official Reading Time: | 10 mins |
| Writing Time: | 120 mins |
| Total Duration: | 130 mins |

| **Questions** | **Time** | **Marks** |
|---|---|---|
| Answer all 12 questions | 120 mins | 120 marks |
| | | 120 Total |

Assignment Project Exam Help
https://powcoder.com
Add WeChat powcoder

**Instructions for Candidates:**

- This is a Closed-book examination.
- Begin each answer on a new page.
- Examination material must not be removed from the examination room.

**Materials**

- Foreign Language Dictionaries are Permitted for Translation Only

**DO NOT COMMENCE WRITING UNTIL INSTRUCTED TO DO SO**

# Mock Examination Do Not Use!

## Basic Gates and Boolean Logic

### Question 1

(a)

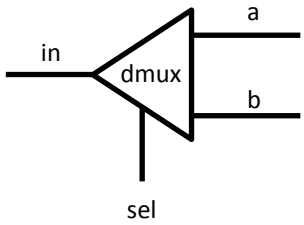

**Published in Mock Exam**
The following diagram shows a one bit de-multiplexor (dmux) chip.

This chip directs the signal from `in` to either `a` or `b` depending on the value of `sel`. The non selected ouput is zero.

Now, given the 1-bit dmux above, draw an implementation for a dmux with four outputs and a two-bit selector. In your diagram assume that `in` remains as one bit.

[4 marks]

**[Total for Question 1: 4 marks]**

Assignment Project Exam Help

https://powcoder.com

Add WeChat powcoder

# Mock Examination Do Not Use!

## Boolean Arithmetic and ALU design

### Question 2

For the following questions you may find the information in Figures 1 and 2 in the appendix of this paper useful.

(a)

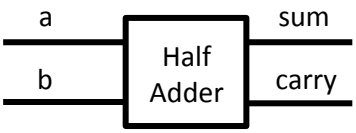

**Published in Mock Exam**
The following is a diagram the interface of a 1 bit half-adder:

a half-adder sums its two input bits to produce a sum bit and a carry bit.

Answer the following:

i.

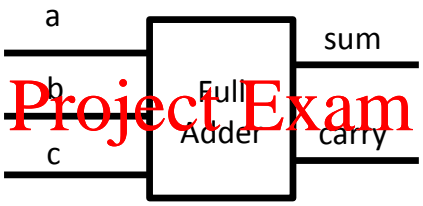

Draw an implementation of a full-adder chip composed from half-adder chips and/or other gates. Recall that the interface for a full adder is:

Assignment Project Exam Help
https://powcoder.com

[7 marks]

ii. Write the code in the PARTS section of a HDL file describing the full-adder you defined in your answer to part (i) above. In your code you must assume that the inputs to the full adder are as labelled in the diagram above.

Add WeChat powcoder

[6 marks]

**[Total for Question 2: 13 marks]**

# Mock Examination Do Not Use!

## Sequential Logic

### Question 3

(a)

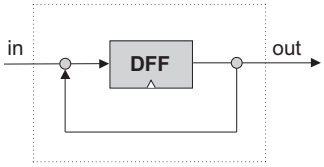

**Published in Mock Exam**
Look at the following diagram for an invalid design for a 1-bit register from figure 3.1 of the textbook.

Answer the following.

i. Briefly explain what is wrong with the design of the register above.
[2 marks]

ii. Draw a correct design for the 1-bit register above and write down the equality that explains the relationship between the `in` and `out` wires.
[4 marks]

**[Total for Question 3: 6 marks]**

Assignment Project Exam Help

## Hack Assembler and Machine Code

### Question 4

For the following questions you may find the information in Figures 3, 4, 5, 6, 7 and 8 in the appendix of this paper useful.

https://powcoder.com

(a) **Published in Mock Exam**
Look at the following Hack machine code:

Add WeChat powcoder

```
0000000000010000
1111110010001000
1111110000010000
0000000000000000
1110001100000001
0000000000000101
1110101010000111
```

Answer the following:

i. Using the instruction formats in Figures 3, 4, 5, 6, and 7 as a guide, write down the Hack assember instructions that are equivalent to this code.
[7 marks]

ii. Describe what the machine code does.
[3 marks]

**[Total for Question 4: 10 marks]**

# Mock Examination Do Not Use!

## Computer Architecture

### Question 5

For the following questions you may find the information in Figures 1, 2, 3, 4, 5, 6, 7 and 8 in the appendix of this paper useful.

(a)

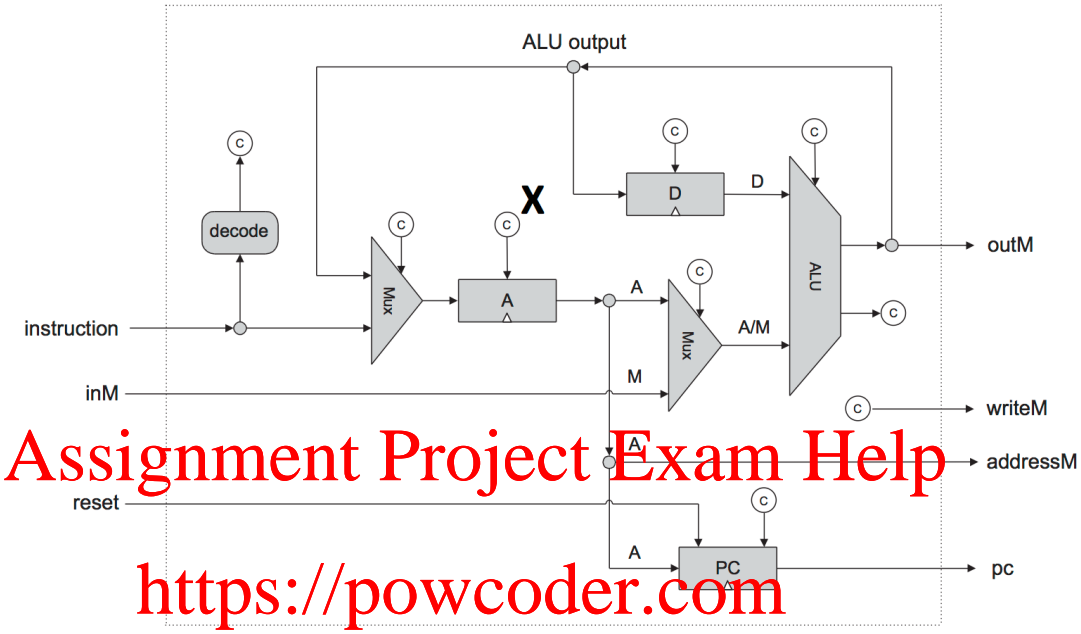

**Published in Mock Exam**

Look at the following partial diagram of a Hack CPU taken from Figure 5.9 of the textbook:

Assignment Project Exam Help
https://powcoder.com
Add WeChat powcoder

Some of the control logic is missing from this diagram. These missing gates and wires are marked with a ⓒ symbol. In the diagram one such section of missing control logic is marked with a large **X**. Given what you know about Hack instruction formats and ALU design, describe in detail what this missing control logic is.

**Hint:** feel free to use the figures in the appendix for some of the information you need.

[6 marks]

**[Total for Question 5: 6 marks]**

# Mock Examination Do Not Use!

## Assembler

### Question 6

(a) **Published in Mock Exam**
Look at the following Hack assembler code:

```
        @X
        D=M
        @END
        D;JGE
        @X
        M=-M
(END)
        @END
        0;JMP
```

Hand-assemble this code by writing out the binary machine code the assembler would produce. For this question you may find the information in Figures 3, 4, 5, 6, and 7 useful.

[9 marks]

**[Total for Question 6: 9 marks]**

Assignment Project Exam Help

## Virtual Machine - Expressions

### Question 7

https://powcoder.com

(a) **Published in Mock Exam**
Translate the following Jack let statement into Hack Virtual Machine language:

Add WeChat powcoder

```
let d = ((2 - x) * y) + 5
```

The variables d, x and y are in memory segment *local* at indexes 2,5 and 7 respectively. Assume there is a function named *multiply* that will take two arguments and return the result of multiplying the two numbers together.

[8 marks]

**[Total for Question 7: 8 marks]**

# Mock Examination Do Not Use!

## Virtual Machine - Subroutines

### Question 8

(a) **Published in Mock Exam**
The Hack Virtual Machine language provides three function related commands:

- call f m
- function f n
- return

i. Briefly describe what the function command does during program execution.

[2 marks]

ii. Briefly describe what the call command does during program execution.

[7 marks]

iii. Briefly describe what the return command does during program execution.

[8 marks]

(b) **Published in Mock Exam**
The Hack Virtual Machine allocates an area of the stack for each active function call. Briefly describe the structure of one of these stack frames immediately after the execution of the function command in a **Jack** method that is declared with N parameters and M local variables.

Assignment Project Exam Help

[9 marks]

https://powcoder.com

**[Total for Question 8: 26 marks]**

## Jack

Add WeChat powcoder

### Question 9

(a) **Published in Mock Exam**
Write a **Jack** program that calls a recursive function to calculate the 7th fibonacci number. The result must be placed in an int variable x.

[8 marks]

**[Total for Question 9: 8 marks]**

# Mock Examination Do Not Use!

## Parsing

### Question 10

(a) **Published in Mock Exam**
Show the two symbol tables for the following code just ater the last variable declaration in the method has been parsed.

```
class BankAccount
{
        // Class variables
        static string key ;
        static int nAccounts ;

        // Instance variables ;
        field string owner ;
        field int balance ;

        method void transfer(int sum, BankAccount b2)
        {
                var Date due ;
                var int j ;
                let i = sum ;
        }
}
```

Assignment Project Exam Help
https://powcoder.com
Add WeChat powcoder

[10 marks]

**[Total for Question 10: 10 marks]**

## Code Generation

### Question 11

(a) **Published in Mock Exam**
Consider the following **Jack** method:

```
method int useless(String x, String y)
{
        var Array local1 ;
        var int local0 ;
        var string local3 ;
}
```

What Hack Virtual Machine language code would implement the following Jack program fragments if they were in the body of the method `useless`?

i. `let local1[7] = x ;`

[6 marks]

ii. `return local0 + 1 ;`

[4 marks]

**[Total for Question 11: 10 marks]**

## Mock Examination Do Not Use!

### Jack OS, Optimisation

### Question 12

(a) **Published in Mock Exam**
How do caches take advantage of temporal and spatial locality to improve the performance of a computer?

[4 marks]

(b) **Published in Mock Exam**
What determines the minimum length of a clock cycle in a processor?

[2 marks]

(c) **Published in Mock Exam**
The Jack Operating System provides a small number of libraries that extend the functionality of the Jack programming language. Excluding support for graphical user interfaces, identify two operating system services that are not provided by the Jack OS but are provided by Linux. In each case explain why the service is important.

[4 marks]

**[Total for Question 12: 10 marks]**

Assignment Project Exam Help

https://powcoder.com

Add WeChat powcoder

# Mock Examination Do Not Use!

## APPENDICES

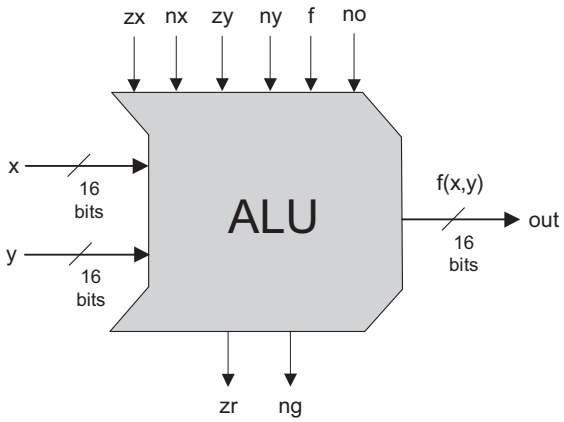


Figure 1: An interface diagram for the ALU. From figure 2.5 of the textbook.

Assignment Project Exam Help

| These bits instruct how to preset the x input | These bits instruct how to preset the y input | This bit selects between + / And | This bit instructs how to postset out | Resulting ALU output |
|---|---|---|---|---|
| zx | nx | zy | ny | f | no | out= |
| if zx then x=0 | if nx then x=!x | if zy then y=0 | if ny then y=!y | if f then out=x+y else out=x&y | if no then out=!out | f(x,y)= |
| 1 | 0 | 1 | 0 | 1 | 0 | 0 |
| 1 | 1 | 1 | 1 | 1 | 1 | 1 |
| 1 | 1 | 1 | 0 | 1 | 0 | -1 |
| 0 | 0 | 1 | 1 | 0 | 0 | x |
| 1 | 1 | 0 | 0 | 0 | 0 | y |
| 0 | 0 | 1 | 1 | 0 | 1 | !x |
| 1 | 1 | 0 | 0 | 0 | 1 | !y |
| 0 | 0 | 1 | 1 | 1 | 1 | -x |
| 1 | 1 | 0 | 0 | 1 | 1 | -y |
| 0 | 1 | 1 | 1 | 1 | 1 | x+1 |
| 1 | 1 | 0 | 1 | 1 | 1 | y+1 |
| 0 | 0 | 1 | 1 | 1 | 0 | x-1 |
| 1 | 1 | 0 | 0 | 1 | 0 | y-1 |
| 0 | 0 | 0 | 0 | 1 | 0 | x+y |
| 0 | 1 | 0 | 0 | 1 | 1 | x-y |
| 0 | 0 | 0 | 1 | 1 | 1 | y-x |
| 0 | 0 | 0 | 0 | 0 | 0 | x&y |
| 0 | 1 | 0 | 1 | 0 | 1 | x\|y |

https://powcoder.com
Add WeChat powcoder

Figure 2: The Hack ALU truth table. From figure 2.6 of the textbook.

# Mock Examination Do Not Use!

*A*-instruction: *@value* // Where *value* is either a non-negative decimal number
// or a symbol referring to such number.

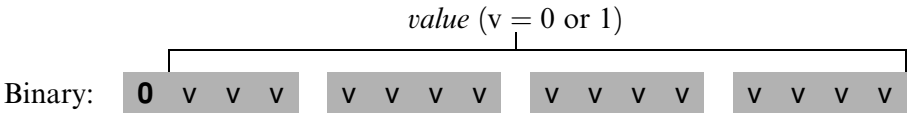


Figure 3: The format of an A-instruction. From page 64 of the text book.

*C*-instruction: *dest=comp;jump* // Either the *dest* or *jump* fields may be empty.
// If *dest* is empty, the "=" is omitted;
// If *jump* is empty, the ";" is omitted.

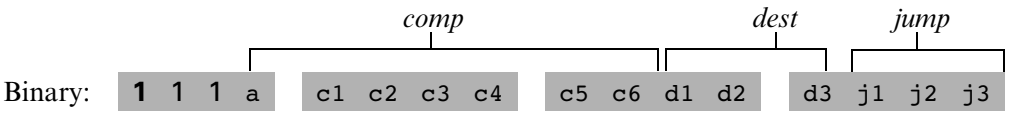


Figure 4: The format of an C-instruction. From page 66 of the text book.

Assignment Project Exam Help

https://powcoder.com

Add WeChat powcoder

| (when a=0) ***comp*** *mnemonic* | c1 | c2 | c3 | c4 | c5 | c6 | (when a=1) ***comp*** *mnemonic* |
|---|---|---|---|---|---|---|---|
| 0 | 1 | 0 | 1 | 0 | 1 | 0 | |
| 1 | 1 | 1 | 1 | 1 | 1 | 1 | |
| -1 | 1 | 1 | 1 | 0 | 1 | 0 | |
| D | 0 | 0 | 1 | 1 | 0 | 0 | |
| A | 1 | 1 | 0 | 0 | 0 | 0 | M |
| !D | 0 | 0 | 1 | 1 | 0 | 1 | |
| !A | 1 | 1 | 0 | 0 | 0 | 1 | !M |
| -D | 0 | 0 | 1 | 1 | 1 | 1 | |
| -A | 1 | 1 | 0 | 0 | 1 | 1 | -M |
| D+1 | 0 | 1 | 1 | 1 | 1 | 1 | |
| A+1 | 1 | 1 | 0 | 1 | 1 | 1 | M+1 |
| D-1 | 0 | 0 | 1 | 1 | 1 | 0 | |
| A-1 | 1 | 1 | 0 | 0 | 1 | 0 | M-1 |
| D+A | 0 | 0 | 0 | 0 | 1 | 0 | D+M |
| D-A | 0 | 1 | 0 | 0 | 1 | 1 | D-M |
| A-D | 0 | 0 | 0 | 1 | 1 | 1 | M-D |
| D&A | 0 | 0 | 0 | 0 | 0 | 0 | D&M |
| D\|A | 0 | 1 | 0 | 1 | 0 | 1 | D\|M |

Figure 5: The meaning of C-instruction Fields. From figure 4.3 of the textbook.

# Mock Examination Do Not Use!

| d1 | d2 | d3 | *Mnemonic* | *Destination (where to store the computed value)* |
|---|---|---|---|---|
| 0 | 0 | 0 | null | The value is not stored anywhere |
| 0 | 0 | 1 | M | Memory[A] (memory register addressed by A) |
| 0 | 1 | 0 | D | D register |
| 0 | 1 | 1 | MD | Memory[A] and D register |
| 1 | 0 | 0 | A | A register |
| 1 | 0 | 1 | AM | A register and Memory[A] |
| 1 | 1 | 0 | AD | A register and D register |
| 1 | 1 | 1 | AMD | A register, Memory[A], and D register |

Figure 6: The meaning of the destination bits of the C-instruction From figure 4.4 of the textbook.

| j1 ($out < 0$) | j2 ($out = 0$) | j3 ($out > 0$) | Mnemonic | Effect |
|---|---|---|---|---|
| 0 | 0 | 0 | null | No jump |
| 0 | 0 | 1 | JGT | If $out > 0$ jump |
| 0 | 1 | 0 | JEQ | If $out = 0$ jump |
| 0 | 1 | 1 | JGE | If $out \geq 0$ jump |
| 1 | 0 | 0 | JLT | If $out < 0$ jump |
| 1 | 0 | 1 | JNE | If $out \neq 0$ jump |
| 1 | 1 | 0 | JLE | If $out \leq 0$ jump |
| 1 | 1 | 1 | JMP | Jump |

**Figure 4.5** The *jump* field of the *C*-instruction. *Out* refers to the ALU output (resulting from the instruction's *comp* part), and *jump* implies "continue execution with the instruction addressed by the A register."

Assignment Project Exam Help
https://powcoder.com
Add WeChat powcoder

Figure 7: The meaning of the jump bits of the C-instruction From figure 4.5 of the textbook.

| *Label* | *RAM address* |
|---|---|
| SP | 0 |
| LCL | 1 |
| ARG | 2 |
| THIS | 3 |
| THAT | 4 |
| R0-R15 | 0-15 |
| SCREEN | 16384 |
| KBD | 24576 |

Figure 8: The predefined symbols in Hack Assembly language. From page 110 of the text book.

# Mock Examination Do Not Use!

## Lexical Elements

```
keyword          ::= 'class' | 'constructor' | 'function' | 'method' | \
                     'field' | 'static' | 'var' | 'int' | 'char' | \
                     'boolean' | 'void' | 'true' | 'false' | 'null' | \
                     'this' | 'let' | 'do' | 'if' | 'else' | 'while' | \
                     'return'
symbol           ::= '{' | '}' | '(' | ')' | '[' | ']' | '.' | \
                     ',' | ';' | '+' | '-' | '*' | '/' | '&' | \
                     '|' | '<' | '>' | '=' | '~' | '
integerConstant  ::= A decimal number in the range 0 .. 32767
stringConstant   ::= '"' A sequence of Unicode characters not including
                         double quote or newline '"'
identifier       ::= A sequence of letters, digits and underscore ('_')
                     not starting with a digit.
```

## Statements

```
statements       ::= statement*
statement        ::= letStatement | ifStatement | whileStatement | \
                     doStatement | returnStatement
letStatement     ::= 'let' varName ('[' expression ']')? '=' expression ';'
ifStatement      ::= 'if' '(' expression ')' '{' statements '}' \
                     ('else' '{' statements '}')?
whileStatement   ::= 'while' '(' expression ')' '{' statements '}'
doStatement      ::= 'do' subroutineCall ';'
returnStatement  ::= 'return' expression? ';'
```

Assignment Project Exam Help
https://powcoder.com
Add WeChat powcoder

## Expressions

```
expression       ::= term (op term)*
term             ::= integerConstant | stringConstant | \
                     keywordConstant | varName | \
                     varName '[' expression ']' | subroutineCall | \
                     '(' expression ')' |  unaryOp term
subroutineCall   ::= subroutineName '(' expressionList ')' |  \
                     (className | varName) '.' subroutineName '(' expressionList ')'
expressionList   ::= (expression (',' expression)*)?
op               ::= '+' | '-' | '*' | '/' | '&' | '|' | '<' | '>' | '='
unaryOp          ::= '-' | '~'
keywordConstant  ::= 'true' | 'false' | 'null' | 'this'
varName          ::= identifier
```

Figure 9: The Jack grammar. From figure 10.5 of the textbook.

**END OF EXAMINATION PAPER**