easy

Circus Math

How many of each picture do you see? Add them up and write the number in the box!

1 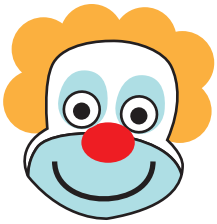 + 1 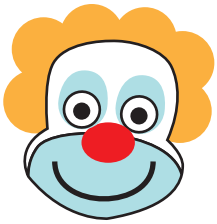 = ☐

2 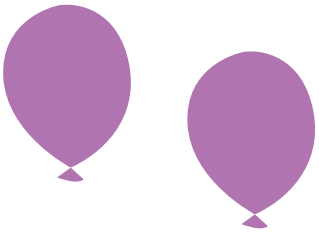 + 2 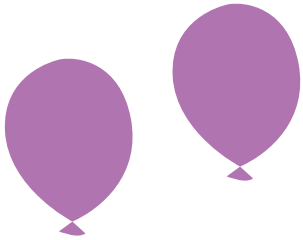 = ☐

2 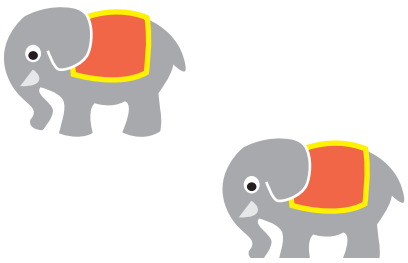 + 1 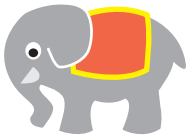 = ☐

© 2007 - 2021 Education.com