CS 303 – Assignment 4

Regina Ho

Question 1 :

a)

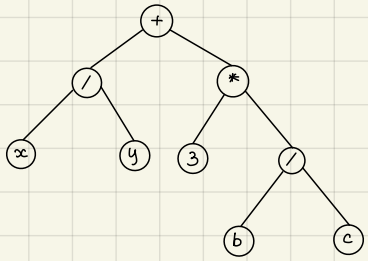

Inorder traversal is : x / y + 3 * b / c

b)

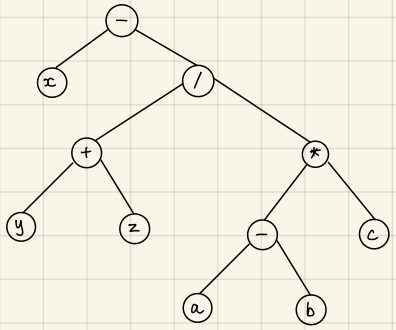

Postorder traversal is : x y z + a b - c * / -

c)

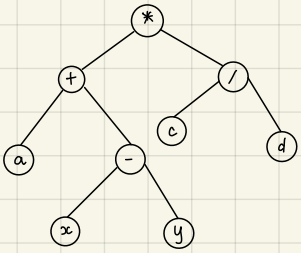

Preorder traversal is : * + a - x y / c d

Question 2 :

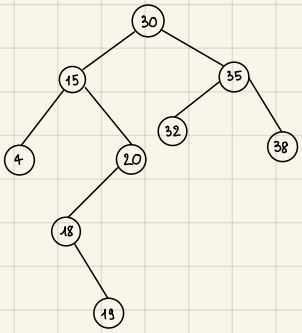