



August 25, 2011

## Contents

Question Type 1: Multiple Choice .....	2
Question Type 2: Fill in the Box .....	4
Question Type 3: Match .....	5
Question Type 4: Distribute .....	6
Question Type 5: Short Answer .....	7
Question Type 6: Fluency .....	8
Question Type 7 (UNUSED) .....	9
Question Type 8: Multiple Correct .....	9
Question Type 9: Create a line or a point on a grid .....	10

**PRIVATE AND CONFIDENTIAL**

Symphony Learning, LLC. • PO Box 5491 • Hanover, NH 03755 • 800.234.3030 • [www.symphonylearning.com](http://www.symphonylearning.com)

## Question Type 1: Multiple Choice

ITEM REVIEWER

Click on the circle.

i

Example 1

ITEM REVIEWER

$\frac{3}{8} + \frac{2}{8} = \square$

☐  $\frac{1}{8}$

☐  $\frac{5}{8}$


☐  $\frac{5}{16}$

☐  $\frac{1}{2}$

i

Example 2

ITEM REVIEWER



How many inches long is this toothbrush?

3 1 7 5


➔

Example 3

**Question Type 2: Fill in the Box**

ITEM REVIEWER

$$a + b = 5$$
$$b + a = 5$$


 Click on the number that goes in the empty box.

6

8



5


3





i


## Question Type 3: Match


ITEM REVIEWER  


 Drag each shape to an empty box to make a circle with the shape above.







































## Question Type 4: Distribute


ITEM REVIEWER


 Drag boxes of pencils on to the desk so that there are 20 pencils on the desk.





 10 Pencils

 10 Pencils

 10 Pencils

 10 Pencils


 10 Pencils




i


## Question Type 5: Short Answer


ITEM REVIEWER



 Manuel left for the market at 4:15 P.M. The clock shows the time that Manuel returned from the market. How long did Manuel's trip to the market take?

minutes

1	2	3
4	5	6
7	8	9
	0	



i

## Question Type 6: Fluency

ITEM REVIEWER

Answer as quickly as you can.

$12 = 10 + \square$

1 2 3 5 10 12 14

i

→

Example 1

ITEM REVIEWER

Answer as quickly as you can.

$42.65 + 3.35 = \square$

1	2	3
4	5	6
7	8	9
.	0	✕

i

→

Example 2



## Question Type 7 (UNUSED)

## Question Type 8: Multiple Correct


ITEM REVIEWER

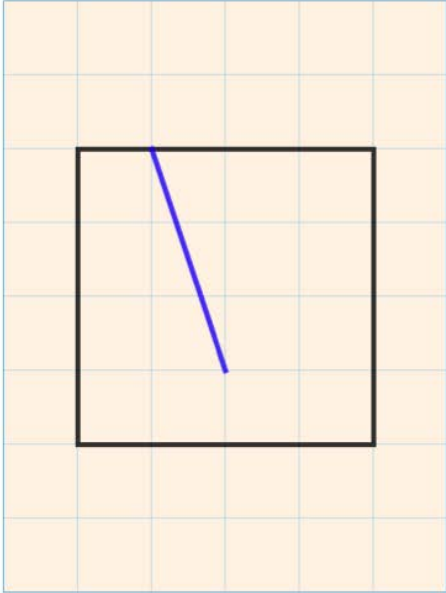
Click on all of the triangles.

i

**Question Type 9: Create a line or a point on a grid.**

ITEM REVIEWER

 Draw a line that will divide the square in half.



i

