Multi Tasking Non Technical Staff and Havaldar CBIC and CBN Examination 2022

Roll Number	3010129229
Candidate Name	ABHISHEK PANDEY
Venue Name	Our Little Angels Home
Exam Date	17/05/2023
Exam Time	3:30 PM - 5:00 PM
Subject	MTS Non Tech Havaldar CBIC and CBN Examination 2022

Section : **Numerical and Mathematical Ability**

Q.1 What is the value of $\frac{13\times4-26}{54-7\times4}$?

Ans
✗ 1. -1
✗ 2. 0
✗ 3. 10
✓ 4. 1

Question Type : **MCQ**
Question ID : **264330137619**
Option 1 ID : **264330539083**
Option 2 ID : **264330539085**
Option 3 ID : **264330539086**
Option 4 ID : **264330539084**
Status : **Answered**
Chosen Option : **4**

Q.2 A alone can do (1/10) part of a work in 8 hours. B alone can do (1/5) part of same work in 4 hours. If they work together, then how many hours will they take to complete (9/16) part of the same work?

Ans
✗ 1. 5 hours
✗ 2. 8 hours
✓ 3. 9 hours
✗ 4. 4 hours

Question Type : **MCQ**
Question ID : **264330137153**
Option 1 ID : **264330537256**
Option 2 ID : **264330537258**
Option 3 ID : **264330537255**
Option 4 ID : **264330537257**
Status : **Answered**
Chosen Option : **2**

Q.3 In covering a distance of 50 km, Somya takes 1 hour more than Sunny. If Somya doubles his speed, then he would take 1 hour less than Sunny. Somya's speed is:

Ans

✔ 1. 12.5 km/hr

✘ 2. 18.4 km/hr

✘ 3. 14.8 km/hr

✘ 4. 15.6 km/hr

Question Type : **MCQ**
Question ID : **264330135122**
Option 1 ID : **264330529426**
Option 2 ID : **264330529423**
Option 3 ID : **264330529425**
Option 4 ID : **264330529424**
Status : **Answered**
Chosen Option : **2**

Q.4 A alone can complete a work in 25 days and B alone can complete the same work in 50 days. If both of them work together, then in 9 days what percent work of the total work will be completed?

Ans

✔ 1. 54 percent

✘ 2. 45 percent

✘ 3. 49 percent

✘ 4. 60 percent

Question Type : **MCQ**
Question ID : **264330139076**
Option 1 ID : **264330544912**
Option 2 ID : **264330544913**
Option 3 ID : **264330544914**
Option 4 ID : **264330544911**
Status : **Answered**
Chosen Option : **1**

Q.5 Find the sum of money invested by a man in a scheme which offers Compound Interest(compounding annually) at a 6% rate of interest per annum if Compound Interest for 2 years is Rs.618.

Ans

✔ 1. Rs.5000

✘ 2. Rs.9000

✘ 3. Rs.4000

✘ 4. Rs.7000

Question Type : **MCQ**
Question ID : **264330135425**
Option 1 ID : **264330530610**
Option 2 ID : **264330530607**
Option 3 ID : **264330530609**
Option 4 ID : **264330530608**
Status : **Answered**
Chosen Option : **2**

Q.6 The average of 10 numbers is 8. If each number is multiplied by 10, then the new average will be:

Ans
✗ 1. 50
✗ 2. 18
✓ 3. 80
✗ 4. 8

Question Type : **MCQ**
Question ID : **264330135111**
Option 1 ID : **264330529382**
Option 2 ID : **264330529380**
Option 3 ID : **264330529381**
Option 4 ID : **264330529379**
Status : **Answered**
Chosen Option : **3**

Q.7 If 20% of a number is (1/6)th of another number, what is the ratio of first number to the second number?

Ans
✗ 1. 5:3
✓ 2. 5:6
✗ 3. 4:5
✗ 4. 4:7

Question Type : **MCQ**
Question ID : **264330135118**
Option 1 ID : **264330529408**
Option 2 ID : **264330529409**
Option 3 ID : **264330529407**
Option 4 ID : **264330529410**
Status : **Answered**
Chosen Option : **2**

Q.8 The value of $8 + [\{12 - (8 \div 2)\} \times (1/4)]$ is:

Ans
✗ 1. 2
✗ 2. 6
✓ 3. 10
✗ 4. 8

Question Type : **MCQ**
Question ID : **264330135108**
Option 1 ID : **264330529369**
Option 2 ID : **264330529370**
Option 3 ID : **264330529367**
Option 4 ID : **264330529368**
Status : **Answered**
Chosen Option : **3**

Q.9 An object travels 20 m in 5 seconds and then another 25 m in 10 seconds. What is the average speed?

Ans

✔ 1. 3 m/sec

✘ 2. 2 m/sec

✘ 3. 5 m/sec

✘ 4. 4 m/sec

Question Type : **MCQ**
Question ID : **264330141012**
Option 1 ID : **264330552397**
Option 2 ID : **264330552396**
Option 3 ID : **264330552398**
Option 4 ID : **264330552395**
Status : **Answered**
Chosen Option : **2**

Q.10 A wholesaler marks his goods at 35% above the cost price but allows a discount of 15% at the time of sale. His gain is:

Ans

✘ 1. 25.50%

✔ 2. 14.75%

✘ 3. 24.85%

✘ 4. 20.45%

Question Type : **MCQ**
Question ID : **264330135117**
Option 1 ID : **264330529405**
Option 2 ID : **264330529404**
Option 3 ID : **264330529403**
Option 4 ID : **264330529406**
Status : **Answered**
Chosen Option : **2**

Q.11 In a class, if 55% of the students are boys and the number of girls is 90, then find the number of boys.

Ans

✘ 1. 135

✘ 2. 198

✘ 3. 120

✔ 4. 110

Question Type : **MCQ**
Question ID : **264330135418**
Option 1 ID : **264330530581**
Option 2 ID : **264330530582**
Option 3 ID : **264330530579**
Option 4 ID : **264330530580**
Status : **Answered**
Chosen Option : **4**

Q.12 The radius of a cylinder is 14 cm. If the height of the cylinder is four times of its radius, then what is the curved surface area of the cylinder?

Ans

✗ 1. $5546\ cm^2$

✗ 2. $4694\ cm^2$

✓ 3. $4928\ cm^2$

✗ 4. $5214\ cm^2$

Question Type : **MCQ**
Question ID : **264330139089**
Option 1 ID : **264330544963**
Option 2 ID : **264330544966**
Option 3 ID : **264330544964**
Option 4 ID : **264330544965**
Status : **Answered**
Chosen Option : **3**

Q.13 The following table shows the number of employees in 5 different companies from the year 2012 to 2018. In the year 2015, the number of employees in company C is how much percent less than company E?

Year/ Company	A	B	C	D	E
2012	242	215	223	211	177
2013	245	163	165	213	211
2014	231	191	221	241	215
2015	198	188	222	223	250
2016	197	240	175	221	254
2017	177	245	268	198	268
2018	158	230	213	215	218

Ans

✗ 1. 16%

✗ 2. 18.8%

✗ 3. 28%

✓ 4. 11.2%

Question Type : **MCQ**
Question ID : **264330138451**
Option 1 ID : **264330542414**
Option 2 ID : **264330542413**
Option 3 ID : **264330542411**
Option 4 ID : **264330542412**
Status : **Answered**
Chosen Option : **4**

Q.14 Rs. 6000 is lent at the rate of 8 percent per annum on compound interest (compounded quarterly). What will be the compound interest of 6 months?

Ans

✓ 1. Rs. 242.4

✗ 2. Rs. 164.6

✗ 3. Rs. 268.6

✗ 4. Rs. 190.5

Question Type : **MCQ**
Question ID : **264330139067**
Option 1 ID : **264330544875**
Option 2 ID : **264330544876**
Option 3 ID : **264330544877**
Option 4 ID : **264330544878**
Status : **Not Answered**
Chosen Option : **--**

Q.15

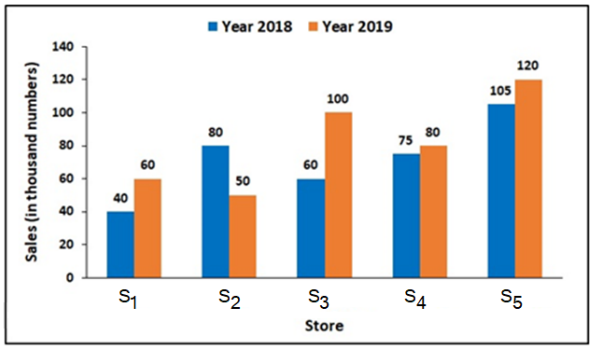

The following bar graph shows the sales of cell phones (in thousand numbers) from five stores of a company during two consecutive years 2018 and 2019.

What is the ratio of the total sale of store S_3 for both years to the total sale of store S_1 for both years?

Ans

✗ 1. 4:5

✗ 2. 7:4

✗ 3. 3:7

✓ 4. 8:5

Question Type : **MCQ**
Question ID : **264330135126**
Option 1 ID : **264330529440**
Option 2 ID : **264330529441**
Option 3 ID : **264330529442**
Option 4 ID : **264330529439**
Status : **Answered**
Chosen Option : **4**

Q.16 $48 \div 4 + A \times 2 - 8 = 14$, find out the value of A.

Ans

✗ 1. 8

✓ 2. 5

✗ 3. 14

✗ 4. 10

Question Type : **MCQ**
Question ID : **264330138435**
Option 1 ID : **264330542350**
Option 2 ID : **264330542347**
Option 3 ID : **264330542349**
Option 4 ID : **264330542348**
Status : **Answered**
Chosen Option : **2**

Q.17 Reenal bought an AC for Rs. 28500 and paid Rs. 600 for transportation. Then she sold it for Rs. 30264. What is her gain%?

Ans

✗ 1. 5%

✗ 2. 8%

✓ 3. 4%

✗ 4. 10%

Question Type : **MCQ**
Question ID : **264330135116**
Option 1 ID : **264330529400**
Option 2 ID : **264330529401**
Option 3 ID : **264330529402**
Option 4 ID : **264330529399**
Status : **Answered**
Chosen Option : **3**

Q.18 40 percent of the cost price of an article is equal to the 24 percent of its selling price. What is the profit percentage?

Ans

✓ 1. 66.66 percent

✗ 2. 60 percent

✗ 3. 52.5 percent

✗ 4. 50 percent

Question Type : **MCQ**
Question ID : **264330137630**
Option 1 ID : **264330539128**
Option 2 ID : **264330539127**
Option 3 ID : **264330539130**
Option 4 ID : **264330539129**
Status : **Answered**
Chosen Option : **1**

Q.19 A girl wants to plant trees in her garden in rows in such a way that the number of trees in each row to be the same. There are 10 rows and the number of trees in each row is 12, what is the number of trees in each row, if there are 5 more rows?

Ans

✗ 1. 12

✓ 2. 8

✗ 3. 6

✗ 4. 10

Question Type : **MCQ**
Question ID : **264330135119**
Option 1 ID : **264330529412**
Option 2 ID : **264330529413**
Option 3 ID : **264330529414**
Option 4 ID : **264330529411**
Status : **Not Answered**
Chosen Option : **--**

Q.20 The ratio of the outer and the inner circumferences of a circular path is 11 : 7. If path is 20 metres wide, then what is the radius of the inner circle?

Ans

✔ 1. 35 metres

✘ 2. 55 metres

✘ 3. 65 metres

✘ 4. 20 metres

Question Type : **MCQ**
Question ID : **264330137168**
Option 1 ID : **264330537318**
Option 2 ID : **264330537317**
Option 3 ID : **264330537316**
Option 4 ID : **264330537315**
Status : **Answered**
Chosen Option : **2**

Section : **Reasoning Ability and Problem Solving**

Q.1 Select the option that is related to the third letter cluster in the same way as the second letter cluster is related to the first letter cluster.
AFN : BDQ :: DLR : ?

Ans

✘ 1. UJE

✔ 2. EJU

✘ 3. JUN

✘ 4. EUJ

Question Type : **MCQ**
Question ID : **264330135000**
Option 1 ID : **264330528937**
Option 2 ID : **264330528935**
Option 3 ID : **264330528938**
Option 4 ID : **264330528936**
Status : **Answered**
Chosen Option : **2**

Q.2

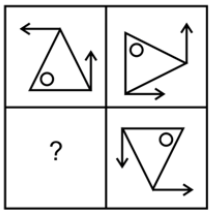

Select the option figure that will replace the question mark (?) in the figure given below to complete the pattern.
(rotation is not allowed)

Ans

✗ 1. 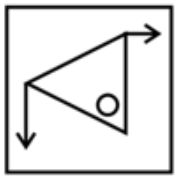

✓ 2. 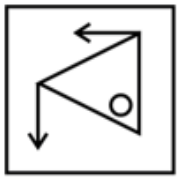

✗ 3. 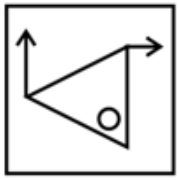

✗ 4. 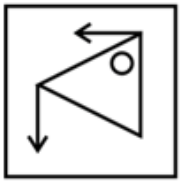

Question Type : **MCQ**
Question ID : **264330135019**
Option 1 ID : **264330529011**
Option 2 ID : **264330529012**
Option 3 ID : **264330529013**
Option 4 ID : **264330529014**
Status : **Answered**
Chosen Option : **2**

Q.3 Which of the following numbers will replace the question mark (?) in the given series?
53, 60, 67, 74, 81, 88, ?

Ans

✗ 1. 93

✗ 2. 104

✓ 3. 95

✗ 4. 98

Question Type : **MCQ**
Question ID : **264330135012**
Option 1 ID : **264330528984**
Option 2 ID : **264330528986**
Option 3 ID : **264330528983**
Option 4 ID : **264330528985**
Status : **Answered**
Chosen Option : **3**

Q.4 Ayaan, Prashant, Ritu, Neeta, Sneha, and Zain are sitting in a row facing south. Sneha and Zain are in the centre. Ayaan and Prashant are at the ends. Ritu is sitting to the immediate left of Ayaan. Who is to the immediate right of Prashant?

Ans

✗ 1. Ritu

✗ 2. Sneha

✓ 3. Neeta

✗ 4. Ayaan

Question Type : **MCQ**
Question ID : **264330135006**
Option 1 ID : **264330528960**
Option 2 ID : **264330528961**
Option 3 ID : **264330528959**
Option 4 ID : **264330528962**
Status : **Answered**
Chosen Option : **3**

Q.5 In a certain code language, 'JAPAN' is written as 'KZPZO'. How will 'GROUP' be written in that language?

Ans

✗ 1. HQQTO

✗ 2. HOTOQ

✓ 3. HQOTQ

✗ 4. HOQTQ

Question Type : **MCQ**
Question ID : **264330134982**
Option 1 ID : **264330528863**
Option 2 ID : **264330528866**
Option 3 ID : **264330528864**
Option 4 ID : **264330528865**
Status : **Answered**
Chosen Option : **3**

Q.6 Select the option that is related to the third word in the same way as the second word is related to the first word.
House : Room :: World : ?

Ans

✗ 1. Face

✗ 2. Bed

✗ 3. Pencil

✓ 4. Continent

Question Type : **MCQ**
Question ID : **264330135001**
Option 1 ID : **264330528941**
Option 2 ID : **264330528942**
Option 3 ID : **264330528940**
Option 4 ID : **264330528939**
Status : **Answered**
Chosen Option : **4**

Q.7 Two statements are given followed by two conclusions numbered I and II. Assuming the statements to be true, even if they seem to be at variance with commonly known facts, decide which of the conclusions logically follow(s) from the statements.

Statements:
All bells are birds.
Some bells are toys.

Conclusions:
I. No bird is a toy.
II. Some toys are birds.

Ans
✗ 1. Only conclusion I follows
✗ 2. Both conclusions I and II follow
✓ 3. Only conclusion II follows
✗ 4. Neither conclusion I nor II follows

Question Type : **MCQ**
Question ID : **264330135009**
Option 1 ID : **264330528971**
Option 2 ID : **264330528973**
Option 3 ID : **264330528972**
Option 4 ID : **264330528974**
Status : **Answered**
Chosen Option : **3**

Q.8 Study the given pattern carefully and select the number that can replace the question mark (?) in it.
First row- 68, 56, 44
Second row- 245, 233, 221
Third row- 97, 85, ?

Ans
✗ 1. 89
✓ 2. 73
✗ 3. 90
✗ 4. 93

Question Type : **MCQ**
Question ID : **264330135014**
Option 1 ID : **264330528992**
Option 2 ID : **264330528991**
Option 3 ID : **264330528994**
Option 4 ID : **264330528993**
Status : **Answered**
Chosen Option : **2**

Q.9 By Interchanging the given two numbers which of the following equation will be not correct?

8 and 2

I. $8 \times 4 - 6 \div 3 + 2 = 14$

II. $6 - 8 \times 3 + 2 \div 1 = 9$

Ans

✔ 1. Only II

✘ 2. Neither I nor II

✘ 3. Both I and II

✘ 4. Only I

Question Type : **MCQ**
Question ID : **264330138846**
Option 1 ID : **264330543992**
Option 2 ID : **264330543994**
Option 3 ID : **264330543993**
Option 4 ID : **264330543991**
Status : **Answered**
Chosen Option : **4**

Q.10 P, Q, R, S and T are sitting around a circular table facing the centre. R is sitting to the immediate left of T. Q is sitting to the immediate left of S and to the immediate right of T. Who is sitting to the immediate right of S?

Ans

✘ 1. T

✘ 2. Q

✘ 3. R

✔ 4. P

Question Type : **MCQ**
Question ID : **264330135007**
Option 1 ID : **264330528966**
Option 2 ID : **264330528964**
Option 3 ID : **264330528965**
Option 4 ID : **264330528963**
Status : **Answered**
Chosen Option : **4**

Q.11

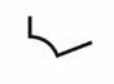

Select the option figure in which the given figure is embedded. (rotation is NOT allowed)

Ans

✗ 1. 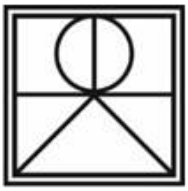

✗ 2. 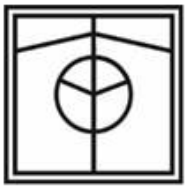

✓ 3. 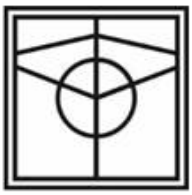

✗ 4. 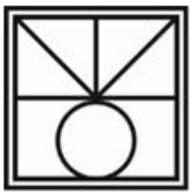

Question Type : **MCQ**
Question ID : **264330138558**
Option 1 ID : **264330542840**
Option 2 ID : **264330542839**
Option 3 ID : **264330542841**
Option 4 ID : **264330542842**
Status : **Answered**
Chosen Option : **3**

Q.12 In a certain code language, 'EAR' is written as '24'. How will 'ICY' be written in that language?

Ans

✓ 1. 37

✗ 2. 42

✗ 3. 38

✗ 4. 34

Question Type : **MCQ**
Question ID : **264330137856**
Option 1 ID : **264330540032**
Option 2 ID : **264330540031**
Option 3 ID : **264330540034**
Option 4 ID : **264330540033**
Status : **Answered**
Chosen Option : **1**

Q.13 In the following question, select the missing number of the given series.

43, 42, 39, 34, 27, ?

Ans
✗ 1. 16
✗ 2. 20
✓ 3. 18
✗ 4. 21

Question Type : **MCQ**
Question ID : **264330135628**
Option 1 ID : **264330531414**
Option 2 ID : **264330531411**
Option 3 ID : **264330531412**
Option 4 ID : **264330531413**
Status : **Answered**
Chosen Option : **3**

Q.14 In a certain code language, 'FIELD' is written as 'LOKRJ' and 'GLOBE' is written as 'MRUHK'. How will 'GLASS' be written in that language?

Ans
✗ 1. MRGZZ
✗ 2. MRHYY
✓ 3. MRGYY
✗ 4. MSGYY

Question Type : **MCQ**
Question ID : **264330133510**
Option 1 ID : **264330523074**
Option 2 ID : **264330523073**
Option 3 ID : **264330523071**
Option 4 ID : **264330523072**
Status : **Answered**
Chosen Option : **3**

Q.15 Three statements are given followed by two conclusions numbered I and II. Assuming the statements to be true, even if they seem to be at variance with commonly known facts, decide which of the conclusions logically follow(s) from the statements.

Statements:
All ocean are oil.
All oil are milk.
All milk are water.

Conclusions:
I. Some water are milk.
II. All milk are ocean.

Ans
✓ 1. Only conclusion I follows
✗ 2. Both conclusions I and II follow
✗ 3. Neither conclusion I nor II follows
✗ 4. Only conclusion II follows

Question Type : **MCQ**
Question ID : **264330135010**
Option 1 ID : **264330528975**
Option 2 ID : **264330528977**
Option 3 ID : **264330528978**
Option 4 ID : **264330528976**
Status : **Answered**
Chosen Option : **1**

Q.16 Which two numbers should be interchanged to make the given equation correct?

$5 \times 7 - 4 + 21 \div 6 = 29$

Ans

✗ 1. 5 and 4

✓ 2. 6 and 7

✗ 3. 21 and 29

✗ 4. 6 and 5

Question Type : **MCQ**
Question ID : **264330135015**
Option 1 ID : **264330528995**
Option 2 ID : **264330528998**
Option 3 ID : **264330528997**
Option 4 ID : **264330528996**
Status : **Answered**
Chosen Option : **2**

Q.17 Which of the following letters will replace the question mark (?) in the given series?

L, N, R, X, F, P, ?

Ans

✗ 1. S

✗ 2. F

✓ 3. B

✗ 4. M

Question Type : **MCQ**
Question ID : **264330134998**
Option 1 ID : **264330528929**
Option 2 ID : **264330528930**
Option 3 ID : **264330528928**
Option 4 ID : **264330528927**
Status : **Answered**
Chosen Option : **3**

Q.18 R is taller than M. M is taller than P. S is taller than R. H is shorter than P. U is taller than N and shorter than H. Who among these is the tallest?

Ans

✗ 1. U

✗ 2. M

✓ 3. S

✗ 4. R

Question Type : **MCQ**
Question ID : **264330135008**
Option 1 ID : **264330528967**
Option 2 ID : **264330528968**
Option 3 ID : **264330528970**
Option 4 ID : **264330528969**
Status : **Answered**
Chosen Option : **3**

Q.19

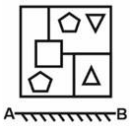

If a mirror is placed on the line AB, then out of the option figures which figure will be the right image of the question figure?

Ans

✗ 1. 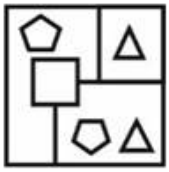

✗ 2. 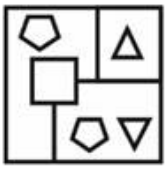

✓ 3. 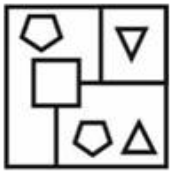

✗ 4. 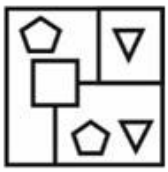

Question Type : **MCQ**
Question ID : **264330138559**
Option 1 ID : **264330542843**
Option 2 ID : **264330542844**
Option 3 ID : **264330542846**
Option 4 ID : **264330542845**
Status : **Answered**
Chosen Option : **3**

Q.20 Select the option that is related to the fifth number in the same way as the second number is related to the first number and fourth number is related to third number.

5 : 50 :: 17 : 170 :: 19 : ?

Ans

✗ 1. 210

✗ 2. 200

✓ 3. 190

✗ 4. 180

Question Type : **MCQ**
Question ID : **264330135630**
Option 1 ID : **264330531422**
Option 2 ID : **264330531420**
Option 3 ID : **264330531421**
Option 4 ID : **264330531419**
Status : **Answered**
Chosen Option : **3**

Section : **General Awareness**

Q.1 The founder of Brahmo Sabha was _____.

Ans

✔ 1. Raja Ram Mohan Roy

✘ 2. Keshab Chandra Sen

✘ 3. Radhakanta Deb

✘ 4. Rabindranath Tagore

Question Type : **MCQ**
Question ID : **264330138919**
Option 1 ID : **264330544283**
Option 2 ID : **264330544286**
Option 3 ID : **264330544285**
Option 4 ID : **264330544284**
Status : **Answered**
Chosen Option : **1**

Q.2 The split in Indian National Congress occured in _____.

Ans

✘ 1. 1903

✘ 2. 1901

✔ 3. 1907

✘ 4. 1905

Question Type : **MCQ**
Question ID : **264330138345**
Option 1 ID : **264330541988**
Option 2 ID : **264330541987**
Option 3 ID : **264330541990**
Option 4 ID : **264330541989**
Status : **Answered**
Chosen Option : **3**

Q.3 Who among the following was awarded with 'Padma Vibhushan' in the year 1986 and choreographed famous song 'Kahe Chhed Mohe' from the movie Devdas and 'Mohe Rang Do Laal' from Bajirao Mastani?

Ans

✔ 1. Birju Maharaj

✘ 2. Bipin Singh

✘ 3. Kelucharan Mohapatra

✘ 4. Uday Shankar

Question Type : **MCQ**
Question ID : **264330134663**
Option 1 ID : **264330527607**
Option 2 ID : **264330527610**
Option 3 ID : **264330527609**
Option 4 ID : **264330527608**
Status : **Answered**
Chosen Option : **1**

Q.4 'Long Walk to Freedom' is an autobiography of _____.

Ans
✔ 1. Nelson Mandela
✘ 2. Jawaharlal Nehru
✘ 3. Benjamin Franklin
✘ 4. Mahatma Gandhi

Question Type : **MCQ**
Question ID : **264330134661**
Option 1 ID : **264330527600**
Option 2 ID : **264330527601**
Option 3 ID : **264330527602**
Option 4 ID : **264330527599**
Status : **Answered**
Chosen Option : **1**

Q.5 The Centre scrapped Article 370 of the Constitution in 2019. This article granted special status to _____.

Ans
✔ 1. Jammu and Kashmir
✘ 2. Uttar Pradesh
✘ 3. Punjab
✘ 4. Himachal Pradesh

Question Type : **MCQ**
Question ID : **264330134690**
Option 1 ID : **264330527715**
Option 2 ID : **264330527717**
Option 3 ID : **264330527718**
Option 4 ID : **264330527716**
Status : **Answered**
Chosen Option : **1**

Q.6 Ustad Zakir Hussain is one of the greatest exponents of _____.

Ans
✘ 1. Sitar
✘ 2. Violin
✔ 3. Tabla
✘ 4. Shehnai

Question Type : **MCQ**
Question ID : **264330134687**
Option 1 ID : **264330527705**
Option 2 ID : **264330527704**
Option 3 ID : **264330527706**
Option 4 ID : **264330527703**
Status : **Answered**
Chosen Option : **3**

Q.7 Olympic Winter Games Beijing 2022 took place in _____.

Ans

✗ 1. April

✓ 2. February

✗ 3. January

✗ 4. March

Question Type : **MCQ**
Question ID : **264330135507**
Option 1 ID : **264330530938**
Option 2 ID : **264330530936**
Option 3 ID : **264330530935**
Option 4 ID : **264330530937**
Status : **Answered**
Chosen Option : **2**

Q.8 Which article of the Indian constitution enshrines the right against exploitation?

Ans

✗ 1. Article 27 and 28

✗ 2. Article 15

✓ 3. Article 23 and 24

✗ 4. Article 21

Question Type : **MCQ**
Question ID : **264330134689**
Option 1 ID : **264330527712**
Option 2 ID : **264330527711**
Option 3 ID : **264330527714**
Option 4 ID : **264330527713**
Status : **Answered**
Chosen Option : **3**

Q.9 Which of the following is a traditional folk dance of Rajasthan?

Ans

✗ 1. Bhangra

✗ 2. Bihu

✓ 3. Ghoomar

✗ 4. Giddha

Question Type : **MCQ**
Question ID : **264330134671**
Option 1 ID : **264330527640**
Option 2 ID : **264330527642**
Option 3 ID : **264330527641**
Option 4 ID : **264330527639**
Status : **Answered**
Chosen Option : **3**

Q.10 The Himalayan mountain range is a type of _____.

Ans
✗ 1. block mountains
✗ 2. accumulated mountains
✓ 3. fold mountains
✗ 4. residual mountains

Question Type : **MCQ**
Question ID : **264330134679**
Option 1 ID : **264330527673**
Option 2 ID : **264330527674**
Option 3 ID : **264330527671**
Option 4 ID : **264330527672**
Status : **Answered**
Chosen Option : **3**

Q.11 Which among the following soils is also known as Regur soil?

Ans
✗ 1. Alluvial
✓ 2. Black
✗ 3. Peaty
✗ 4. Laterite

Question Type : **MCQ**
Question ID : **264330134653**
Option 1 ID : **264330527570**
Option 2 ID : **264330527567**
Option 3 ID : **264330527568**
Option 4 ID : **264330527569**
Status : **Answered**
Chosen Option : **2**

Q.12 Four ashrams were recognised by Brahmins around the time when Jainism and Buddhism were becoming popular. Which of the following was NOT a recognised ashrama?

Ans
✗ 1. Grihastha
✗ 2. Vanaprastha
✓ 3. Parmarth
✗ 4. Brahmacharya

Question Type : **MCQ**
Question ID : **264330138342**
Option 1 ID : **264330541976**
Option 2 ID : **264330541978**
Option 3 ID : **264330541977**
Option 4 ID : **264330541975**
Status : **Answered**
Chosen Option : **2**

Q.13 The Third Battle of Panipat took place in _____.

Ans

✗ 1. 1757

✗ 2. 1754

✓ 3. 1761

✗ 4. 1765

Question Type : **MCQ**
Question ID : **264330135498**
Option 1 ID : **264330530900**
Option 2 ID : **264330530902**
Option 3 ID : **264330530899**
Option 4 ID : **264330530901**
Status : **Answered**
Chosen Option : **3**

Q.14 Cytology is the study of _____.

Ans

✗ 1. Chloroplasts

✗ 2. Genes

✓ 3. Cells

✗ 4. Tissues

Question Type : **MCQ**
Question ID : **264330134675**
Option 1 ID : **264330527657**
Option 2 ID : **264330527658**
Option 3 ID : **264330527656**
Option 4 ID : **264330527655**
Status : **Answered**
Chosen Option : **3**

Q.15 Which among the following is an example of Angiosperm in Plant Kingdom?

Ans

✗ 1. Chara

✗ 2. Funaria

✗ 3. Pinus

✓ 4. Tomato

Question Type : **MCQ**
Question ID : **264330135491**
Option 1 ID : **264330530872**
Option 2 ID : **264330530873**
Option 3 ID : **264330530871**
Option 4 ID : **264330530874**
Status : **Answered**
Chosen Option : **2**

Q.16 Major Dhyan Chand was famous for which sport?

Ans

✗ 1. Volleyball

✗ 2. Football

✗ 3. Polo

✓ 4. Field hockey

Question Type : **MCQ**
Question ID : **264330134691**
Option 1 ID : **264330527720**
Option 2 ID : **264330527719**
Option 3 ID : **264330527722**
Option 4 ID : **264330527721**
Status : **Answered**
Chosen Option : **4**

Q.17 As per census 2011, what is the position of Maharashtra with respect to the total population in India?

Ans

✓ 1. Second

✗ 2. First

✗ 3. Third

✗ 4. Fourth

Question Type : **MCQ**
Question ID : **264330135495**
Option 1 ID : **264330530888**
Option 2 ID : **264330530887**
Option 3 ID : **264330530889**
Option 4 ID : **264330530890**
Status : **Answered**
Chosen Option : **1**

Q.18 Who is the supreme commander of the defence forces of India?

Ans

✗ 1. Prime minister of India

✓ 2. President of India

✗ 3. Chief of Army Staff

✗ 4. Chief Justice of India

Question Type : **MCQ**
Question ID : **264330138907**
Option 1 ID : **264330544237**
Option 2 ID : **264330544236**
Option 3 ID : **264330544238**
Option 4 ID : **264330544235**
Status : **Answered**
Chosen Option : **2**

Q.19 According to 2011 Census, what is the population density of India?

Ans

✗ 1. 356 persons per square kilometre

✓ 2. 382 persons per square kilometre

✗ 3. 482 persons per square kilometre

✗ 4. 495 persons per square kilometre

Question Type : **MCQ**
Question ID : **264330137930**
Option 1 ID : **264330540329**
Option 2 ID : **264330540327**
Option 3 ID : **264330540330**
Option 4 ID : **264330540328**
Status : **Answered**
Chosen Option : **2**

Q.20 _____ refers to a method adopted by the Central Bank to persuade or convince the commercial banks to advance credit in the economic interest of the country.

Ans

✗ 1. Marginal Standing Facility

✗ 2. Credit Rationing

✓ 3. Moral Suasion

✗ 4. Margin Requirements

Question Type : **MCQ**
Question ID : **264330134668**
Option 1 ID : **264330527627**
Option 2 ID : **264330527628**
Option 3 ID : **264330527630**
Option 4 ID : **264330527629**
Status : **Marked For Review**
Chosen Option : **2**

Q.21 Negative ions that consist of a single atom are named by adding the suffix _____ to the stem of the name of the element.

Ans

✓ 1. -ide

✗ 2. -ous

✗ 3. -onium

✗ 4. -ic

Question Type : **MCQ**
Question ID : **264330135489**
Option 1 ID : **264330530865**
Option 2 ID : **264330530864**
Option 3 ID : **264330530863**
Option 4 ID : **264330530866**
Status : **Not Answered**
Chosen Option : **--**

Q.22 In February 2022, Cabinet approved implementation of Ayushman Bharat Digital Mission. Which ministry of central government launched the Ayushman Bharat Yojana across the country?

Ans

✗ 1. Ministry of Women and Child Development

✗ 2. Ministry of Ayush

✗ 3. Ministry of Education

✓ 4. Ministry of Health and Family Welfare

Question Type : **MCQ**
Question ID : **264330134669**
Option 1 ID : **264330527631**
Option 2 ID : **264330527634**
Option 3 ID : **264330527632**
Option 4 ID : **264330527633**
Status : **Marked For Review**
Chosen Option : **4**

Q.23 When volcano erupts on Earth, the erupted material is typically a liquid rock known as _____.

Ans

✗ 1. Plasma

✗ 2. Mercury

✗ 3. Hailstone

✓ 4. Lava

Question Type : **MCQ**
Question ID : **264330135492**
Option 1 ID : **264330530876**
Option 2 ID : **264330530878**
Option 3 ID : **264330530875**
Option 4 ID : **264330530877**
Status : **Answered**
Chosen Option : **4**

Q.24 The Amaravati School of art was developed under the patronage of _____.

Ans

✓ 1. Satavahanas

✗ 2. Cheras

✗ 3. Palas

✗ 4. Cholas

Question Type : **MCQ**
Question ID : **264330138898**
Option 1 ID : **264330544200**
Option 2 ID : **264330544201**
Option 3 ID : **264330544202**
Option 4 ID : **264330544199**
Status : **Marked For Review**
Chosen Option : **1**

Q.25 India has celebrated 76th Independence day in which year?

Ans
✗ 1. 2019
✗ 2. 2018
✓ 3. 2022
✗ 4. 2021

Question Type : **MCQ**
Question ID : **264330138322**
Option 1 ID : **264330541897**
Option 2 ID : **264330541898**
Option 3 ID : **264330541895**
Option 4 ID : **264330541896**
Status : **Answered**
Chosen Option : **3**

Section : **English Language and Comprehension**

Q.1 Choose the word that is opposite in meaning to the given word.

Absorb

Ans
✗ 1. Reconcile
✗ 2. Dwindle
✓ 3. Dismiss
✗ 4. Permit

Question Type : **MCQ**
Question ID : **264330136865**
Option 1 ID : **264330536148**
Option 2 ID : **264330536150**
Option 3 ID : **264330536149**
Option 4 ID : **264330536147**
Status : **Answered**
Chosen Option : **3**

Q.2 Identify the segment that contains a grammatical error. If there is no error, select 'No error'

Droughts effect water supply in Southern/ Spain, which is increasingly turning towards/ seawater desalination to meet its water needs.

Ans
✗ 1. seawater desalination to meet its water needs.
✗ 2. Spain, which is increasingly turning towards
✓ 3. Droughts effect water supply in Southern
✗ 4. No error

Question Type : **MCQ**
Question ID : **264330136291**
Option 1 ID : **264330533945**
Option 2 ID : **264330533944**
Option 3 ID : **264330533943**
Option 4 ID : **264330533946**
Status : **Answered**
Chosen Option : **3**

Q.3 Choose the word that can substitute the given group of words.

A ground where the last funeral rites are performed

Ans
- ✗ 1. Tomb
- ✗ 2. Barracks
- ✗ 3. Mortuary
- ✓ 4. Crematorium

Question Type : **MCQ**
Question ID : **264330135270**
Option 1 ID : **264330529998**
Option 2 ID : **264330529995**
Option 3 ID : **264330529996**
Option 4 ID : **264330529997**
Status : **Answered**
Chosen Option : **4**

Q.4 A sentence has been given with a blank to be filled with an appropriate option. Choose the correct alternative.
Nigeria _____ restrictions in place since 2015 in a bid to boost local production.

Ans
- ✗ 1. have had
- ✓ 2. has had
- ✗ 3. had has
- ✗ 4. have has

Question Type : **MCQ**
Question ID : **264330136776**
Option 1 ID : **264330535807**
Option 2 ID : **264330535809**
Option 3 ID : **264330535808**
Option 4 ID : **264330535810**
Status : **Answered**
Chosen Option : **2**

Q.5 Select the appropriate antonym for the underlined word.

We will brush out the <u>damp</u> hair.

Ans
- ✗ 1. moist
- ✗ 2. sticky
- ✓ 3. droughty
- ✗ 4. saturated

Question Type : **MCQ**
Question ID : **264330134816**
Option 1 ID : **264330528204**
Option 2 ID : **264330528203**
Option 3 ID : **264330528205**
Option 4 ID : **264330528206**
Status : **Answered**
Chosen Option : **3**

Q.6 In the following question, out of the given four alternatives, select the alternative which best expresses the meaning of the Idiom/Phrase.

Hard/tough nut to crack

Ans

✗ 1. Good for nothing

✗ 2. To understand clearly

✓ 3. A difficult person, problem or situation

✗ 4. Not being able to enjoy oneself

Question Type : **MCQ**
Question ID : **264330134818**
Option 1 ID : **264330528212**
Option 2 ID : **264330528214**
Option 3 ID : **264330528211**
Option 4 ID : **264330528213**
Status : **Answered**
Chosen Option : **3**

Q.7 Choose the incorrectly spelt word.

Ans

✗ 1. Source

✓ 2. Positon

✗ 3. Serious

✗ 4. Continue

Question Type : **MCQ**
Question ID : **264330134819**
Option 1 ID : **264330528217**
Option 2 ID : **264330528216**
Option 3 ID : **264330528215**
Option 4 ID : **264330528218**
Status : **Answered**
Chosen Option : **2**

Q.8 Find the part of the given sentence that has an error in it. If there is no error, choose 'No error'.

Until few decades ago, researchers believed the moon was completely dry.

Ans

✗ 1. researchers believed the moon

✗ 2. No error

✓ 3. Until few decades ago,

✗ 4. was completely dry.

Question Type : **MCQ**
Question ID : **264330134799**
Option 1 ID : **264330528140**
Option 2 ID : **264330528142**
Option 3 ID : **264330528139**
Option 4 ID : **264330528141**
Status : **Answered**
Chosen Option : **1**

Q.9 Select the most appropriate option to fill in the blank.

Some health experts optimistically argue that disinfecting indoor spaces with light could be a _____.

Ans

✗ 1. interchanger

✗ 2. hand over

✗ 3. roundabout

✓ 4. game-changer

Question Type : **MCQ**
Question ID : **264330134822**
Option 1 ID : **264330528228**
Option 2 ID : **264330528229**
Option 3 ID : **264330528227**
Option 4 ID : **264330528230**
Status : **Answered**
Chosen Option : **4**

Q.10 Improve the underlined part of the sentence. Choose 'No improvement' as an answer if the sentence is grammatically correct.
The loft is <u>fill in</u> hay for the winter.

Ans

✗ 1. fill with

✗ 2. fills with

✗ 3. No improvement

✓ 4. filled with

Question Type : **MCQ**
Question ID : **264330134454**
Option 1 ID : **264330526787**
Option 2 ID : **264330526789**
Option 3 ID : **264330526790**
Option 4 ID : **264330526788**
Status : **Answered**
Chosen Option : **4**

Q.11 In the following question, out of the given four alternatives, select the alternative which best expresses the meaning of the Idiom/Phrase.

To mind one's P's and Q's

Ans

✗ 1. To make amends after a fight

✗ 2. To supervise something carefully

✓ 3. To be polite and careful in one's behaviour and speech

✗ 4. To write English alphabets accurately

Question Type : **MCQ**
Question ID : **264330135276**
Option 1 ID : **264330530019**
Option 2 ID : **264330530022**
Option 3 ID : **264330530021**
Option 4 ID : **264330530020**
Status : **Answered**
Chosen Option : **3**

Q.12 Select the appropriate synonym for the underlined word.

Photosynthesis can be <u>hindered</u> by extreme temperatures.

Ans

✗ 1. tolerated

✗ 2. revert

✓ 3. discouraged

✗ 4. gained

Question Type : **MCQ**
Question ID : **264330134813**
Option 1 ID : **264330528194**
Option 2 ID : **264330528193**
Option 3 ID : **264330528192**
Option 4 ID : **264330528191**
Status : **Answered**
Chosen Option : **3**

Q.13 Fill in the blank with the most appropriate option.

Then Bheeshma entered their lives with his _____ lion's laugh.

Ans

✓ 1. large

✗ 2. elephantine

✗ 3. moment

✗ 4. narrow

Question Type : **MCQ**
Question ID : **264330136715**
Option 1 ID : **264330535572**
Option 2 ID : **264330535574**
Option 3 ID : **264330535573**
Option 4 ID : **264330535571**
Status : **Answered**
Chosen Option : **1**

Q.14 Four sentences are given, out of which three have spelling errors. Choose the sentence with all correctly spelt words.

Ans

✗ 1.
The goal of this endeiavor is to create significant ties for your city.

✓ 2.
The person who received the alert doesn't know when it happened.

✗ 3.
Never interupt an earnest or apparently interesting conversation.

✗ 4. Life is complicated, and there's a lot to be gratful for.

Question Type : **MCQ**
Question ID : **264330136714**
Option 1 ID : **264330535569**
Option 2 ID : **264330535568**
Option 3 ID : **264330535567**
Option 4 ID : **264330535570**
Status : **Answered**
Chosen Option : **2**

Q.15 Find the part of the given sentence that has an error in it. If there is no error, choose 'No error'.

We don't know exactly when first stars formed.

Ans
✗ 1. We don't know
✓ 2. exactly when first
✗ 3. No error
✗ 4. stars formed.

Question Type : **MCQ**
Question ID : **264330135309**
Option 1 ID : **264330530147**
Option 2 ID : **264330530148**
Option 3 ID : **264330530150**
Option 4 ID : **264330530149**
Status : **Answered**
Chosen Option : **2**

Q.16 Improve the underlined part of the sentence. Choose 'No improvement' as an answer if the sentence is grammatically correct.

This has <u>sharp decreased</u> the cases of water-borne diseases.

Ans
✗ 1. No improvement
✓ 2. sharply decreased
✗ 3. sharp decrease
✗ 4. sharper decreases

Question Type : **MCQ**
Question ID : **264330134828**
Option 1 ID : **264330528254**
Option 2 ID : **264330528252**
Option 3 ID : **264330528251**
Option 4 ID : **264330528253**
Status : **Answered**
Chosen Option : **2**

Q.17 Choose the word that can substitute the given group of words.

Liable to catch fire easily

Ans
✓ 1. Inflammable
✗ 2. Agnostic
✗ 3. Incombustible
✗ 4. Venial

Question Type : **MCQ**
Question ID : **264330134812**
Option 1 ID : **264330528188**
Option 2 ID : **264330528187**
Option 3 ID : **264330528189**
Option 4 ID : **264330528190**
Status : **Answered**
Chosen Option : **1**

Q.18 A sentence has been given with a blank to be filled with an appropriate option. Choose the correct alternative.

I did not _____ everyone all at once.

Ans

✗ 1. loose

✗ 2. losing

✓ 3. lose

✗ 4. lost

Question Type : **MCQ**
Question ID : **264330134803**
Option 1 ID : **264330528157**
Option 2 ID : **264330528158**
Option 3 ID : **264330528155**
Option 4 ID : **264330528156**
Status : **Answered**
Chosen Option : **1**

Q.19 Select the most appropriate synonym to substitute the bracketed word in the given sentence.

So can our community leaders come up with a plan of action to help (alleviate) this problem?

Ans

✗ 1. Falter

✗ 2. Aggravate

✓ 3. Diminish

✗ 4. Altruistic

Question Type : **MCQ**
Question ID : **264330136734**
Option 1 ID : **264330535644**
Option 2 ID : **264330535646**
Option 3 ID : **264330535645**
Option 4 ID : **264330535643**
Status : **Answered**
Chosen Option : **1**

Q.20 Select the most appropriate option to substitute the bracketed segment in the given sentence. If there is no need to substitute it, select 'no substitution required'.

We were asked by (Jane's aunt where she was last night.)

Ans

✗ 1. Jane aunt's where she was last night?

✗ 2. Jane's aunt where was she was last night?

✗ 3. Jane's aunt where was she last night.

✓ 4. No substitution required

Question Type : **MCQ**
Question ID : **264330136294**
Option 1 ID : **264330533956**
Option 2 ID : **264330533957**
Option 3 ID : **264330533955**
Option 4 ID : **264330533958**
Status : **Answered**
Chosen Option : **4**

Comprehension:

In the following passage some of the words have been deleted. Read the passage carefully and select the correct answer for the given blank out of the four alternatives.

Gardenia is one of the most (1) _____ flowers, producing one of the most beloved scents in the garden world. Fall or spring is the best time to (2) _____ this shrub in warmer climates. It also (3) _____ a fragrant houseplant, though it can be fussy about indoor humidity. Container plants can be (4) _____ outdoors during summer and returned to moderate indoor temperatures in the (5) _____.

SubQuestion No : 21

Q.21 Select the most appropriate option to fill in the blank No. 1.

Ans

✗ 1. soluble

✗ 2. polluted

✗ 3. stenchy

✓ 4. fragrant

Question Type : **MCQ**
Question ID : **264330136856**
Option 1 ID : **264330536112**
Option 2 ID : **264330536114**
Option 3 ID : **264330536111**
Option 4 ID : **264330536113**
Status : **Answered**
Chosen Option : **4**

Comprehension:

In the following passage some of the words have been deleted. Read the passage carefully and select the correct answer for the given blank out of the four alternatives.

Gardenia is one of the most (1) _____ flowers, producing one of the most beloved scents in the garden world. Fall or spring is the best time to (2) _____ this shrub in warmer climates. It also (3) _____ a fragrant houseplant, though it can be fussy about indoor humidity. Container plants can be (4) _____ outdoors during summer and returned to moderate indoor temperatures in the (5) _____.

SubQuestion No : 22

Q.22 Select the most appropriate option to fill in the blank No. 2.

Ans

✗ 1. train

✗ 2. host

✗ 3. stamp

✓ 4. plant

Question Type : **MCQ**
Question ID : **264330136857**
Option 1 ID : **264330536115**
Option 2 ID : **264330536116**
Option 3 ID : **264330536117**
Option 4 ID : **264330536118**
Status : **Answered**
Chosen Option : **4**

Comprehension:

In the following passage some of the words have been deleted. Read the passage carefully and select the correct answer for the given blank out of the four alternatives.

Gardenia is one of the most (1) _____ flowers, producing one of the most beloved scents in the garden world. Fall or spring is the best time to (2) _____ this shrub in warmer climates. It also (3) _____ a fragrant houseplant, though it can be fussy about indoor humidity. Container plants can be (4) _____ outdoors during summer and returned to moderate indoor temperatures in the (5) _____.

SubQuestion No : 23

Q.23 Select the most appropriate option to fill in the blank No. 3.

Ans

✗ 1. make

✓ 2. makes

✗ 3. making

✗ 4. made

Question Type : **MCQ**
Question ID : **264330136858**
Option 1 ID : **264330536119**
Option 2 ID : **264330536122**
Option 3 ID : **264330536121**
Option 4 ID : **264330536120**
Status : **Answered**
Chosen Option : **2**

Comprehension:

In the following passage some of the words have been deleted. Read the passage carefully and select the correct answer for the given blank out of the four alternatives.

Gardenia is one of the most (1) _____ flowers, producing one of the most beloved scents in the garden world. Fall or spring is the best time to (2) _____ this shrub in warmer climates. It also (3) _____ a fragrant houseplant, though it can be fussy about indoor humidity. Container plants can be (4) _____ outdoors during summer and returned to moderate indoor temperatures in the (5) _____.

SubQuestion No : 24

Q.24 Select the most appropriate option to fill in the blank No. 4.

Ans

✗ 1. classified

✗ 2. sorted

✓ 3. placed

✗ 4. sailed

Question Type : **MCQ**
Question ID : **264330136859**
Option 1 ID : **264330536126**
Option 2 ID : **264330536125**
Option 3 ID : **264330536124**
Option 4 ID : **264330536123**
Status : **Answered**
Chosen Option : **3**

Comprehension:

In the following passage some of the words have been deleted. Read the passage carefully and select the correct answer for the given blank out of the four alternatives.

Gardenia is one of the most (1) _____ flowers, producing one of the most beloved scents in the garden world. Fall or spring is the best time to (2) _____ this shrub in warmer climates. It also (3) _____ a fragrant houseplant, though it can be fussy about indoor humidity. Container plants can be (4) _____ outdoors during summer and returned to moderate indoor temperatures in the (5) _____.

SubQuestion No : 25

Q.25 Select the most appropriate option to fill in the blank No. 5.

Ans

✗ 1. climate

✗ 2. arena

✗ 3. tropics

✓ 4. fall

Question Type : **MCQ**
Question ID : **264330136860**
Option 1 ID : **264330536128**
Option 2 ID : **264330536129**
Option 3 ID : **264330536127**
Option 4 ID : **264330536130**
Status : **Answered**
Chosen Option : **4**