Nombre: _____ Fecha: _____

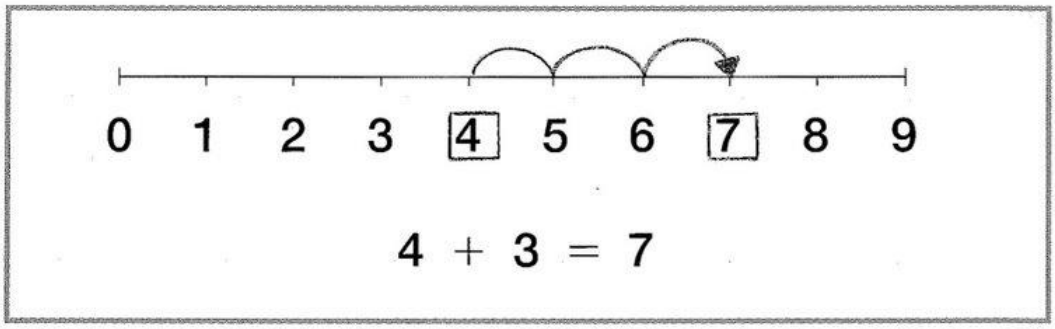

6. Escribe la suma.

1. 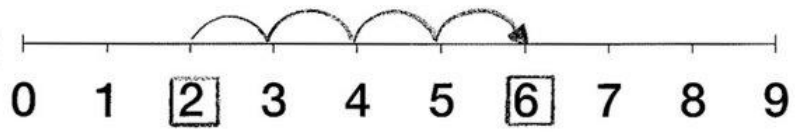

2 + 4 = 6

2. 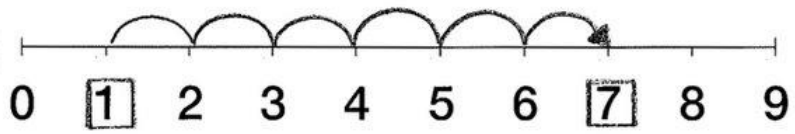

1 + ___ = ___

3. 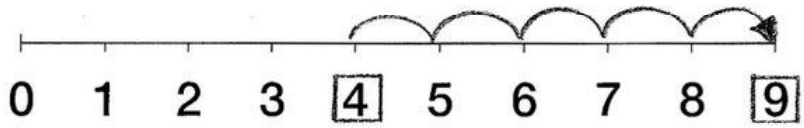

___ + ___ = ___

4. 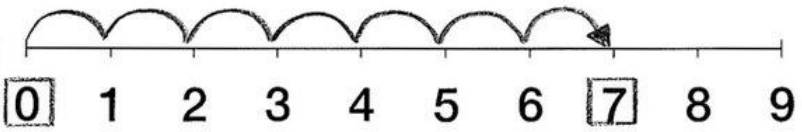

___ + ___ = ___

5. 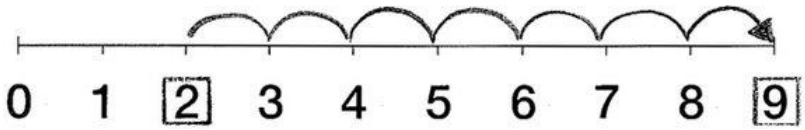

___ + ___ = ___

6. 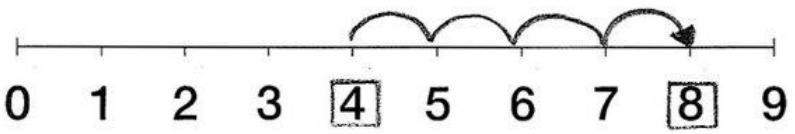

___ + ___ = ___

7. 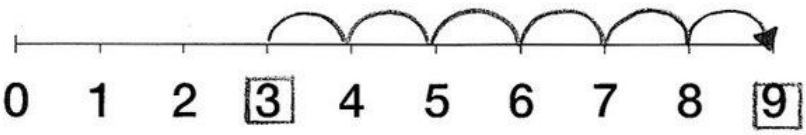

___ + ___ = ___

www.primerodecarlos.blogspot.com

Nombre: _____ Fecha: _____

7. Completa.

1 $4 + 5 = \underline{9}$ → 0 1 2 3 [4] 5 6 7 8 [9]

2 $0 + 7 = \_\_$ → 0 1 2 3 4 5 6 7 8 9

3 $2 + 6 = \_\_$ → 0 1 2 3 4 5 6 7 8 9

8. Observa y completa.

1 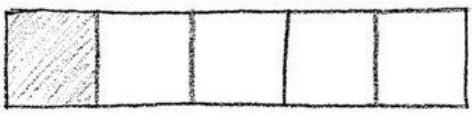 $1 + \underline{4} = \boxed{5}$

2 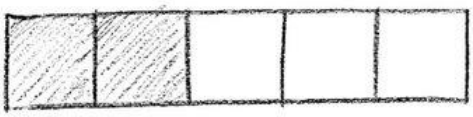 $2 + \_\_ = \square$

3 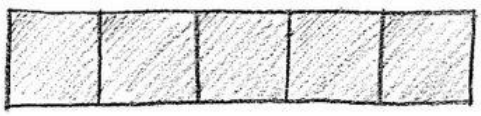 $5 + \_\_ = \square$

4 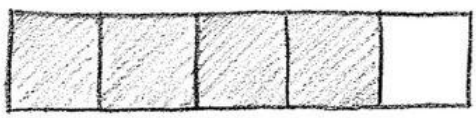 $\_\_ + 1 = \square$

5 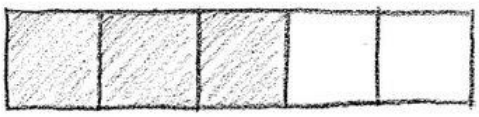 $\_\_ + \_\_ = \square$

6 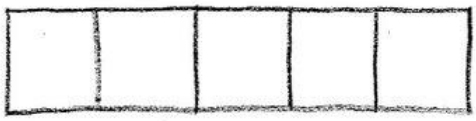 $0 + \_\_ = \square$

www.primerodecarlos.blogspot.com

Nombre: _____ Fecha: _____

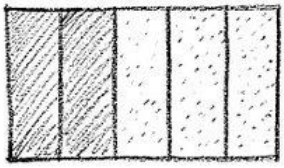

$$\begin{array}{r} 2 \\ +\ 3 \\ \hline \end{array}$$

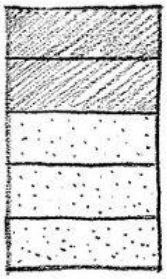

2 + 3 = 5

9. Suma.

1. 8 + 1 = 9
2. 3 + 0 = ☐
3. 4 + 3 = ☐
4. 3 + 5 = ☐
5. 7 + 2 = ☐
6. 2 + 6 = ☐
7. 0 + 5 = ☐
8. 1 + 4 = ☐
9. 0 + 8 = ☐
10. 3 + 3 = ☐
11. 4 + 4 = ☐
12. 5 + 4 = ☐

10. Completa y suma.

1. $\begin{array}{r} 6 \\ +\ 3 \\ \hline \end{array}$ 6 + 3 = 9
2. $\begin{array}{r} 2 \\ +\ 3 \\ \hline \end{array}$ 2 + 3 = ☐
3. $\begin{array}{r} 0 \\ +\ 5 \\ \hline \end{array}$ 0 + 5 = ☐
4. $\begin{array}{r} 4 \\ +\ 2 \\ \hline \end{array}$ 4 + 2 = ☐
5. $\begin{array}{r} 3 \\ +\ 4 \\ \hline \end{array}$ 3 + 4 = ☐
6. $\begin{array}{r} 1 \\ +\ 7 \\ \hline \end{array}$ 1 + 7 = ☐

www.primerodecarlos.blogspot.com