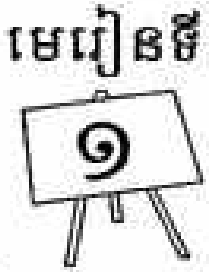

ទំហំ

ការប្រៀបធៀប

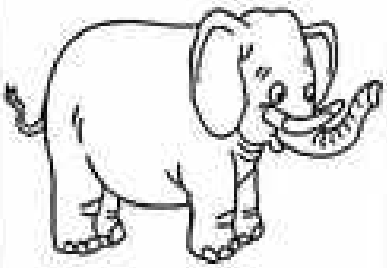

ធំជាង

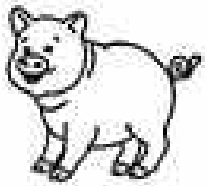

តូចជាង

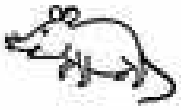

តូចជាងគេ

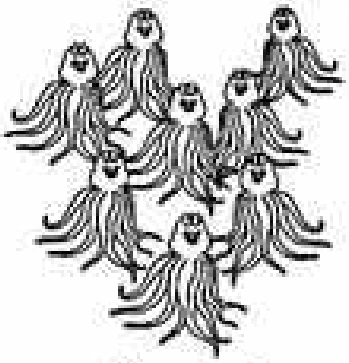

ច្រើនជាង

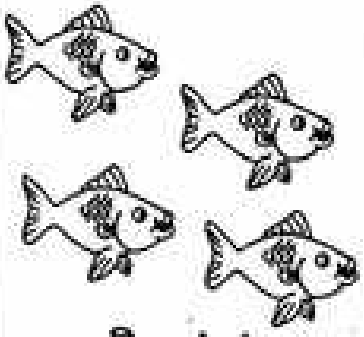

តិចជាង

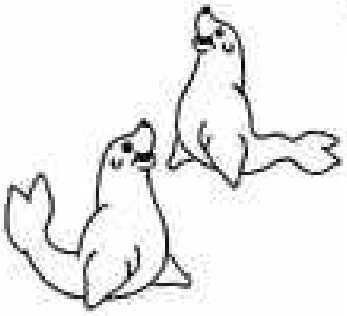

តិចជាងគេ

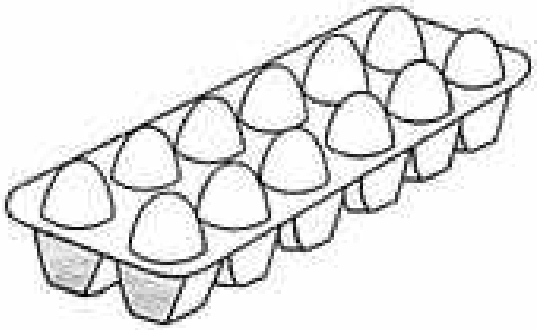

មាន

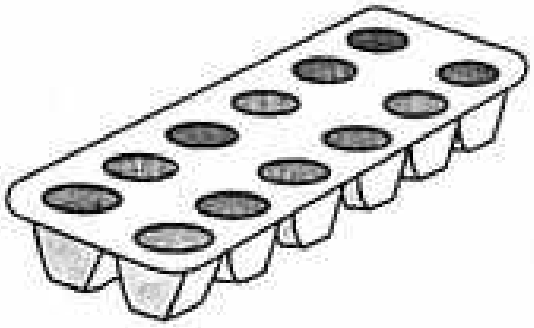

គ្មាន

លំហាត់

ចូរវង់ចម្លើយ

១. តើរូបណាធំជាងគេ?

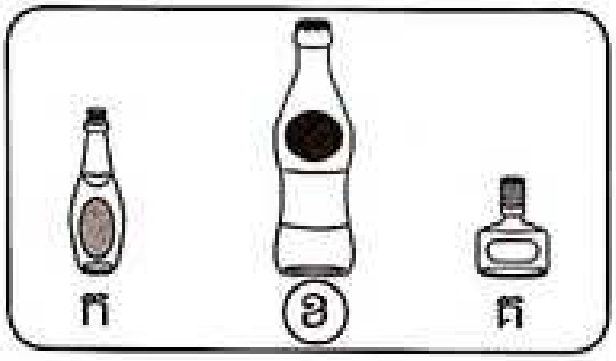

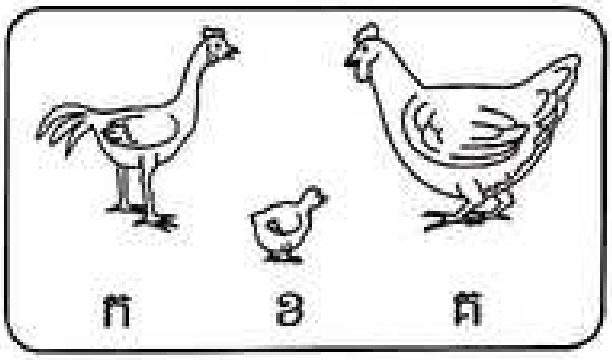

២. តើរូបណាច្រើនជាងគេ?

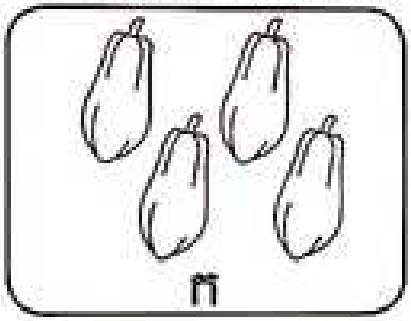

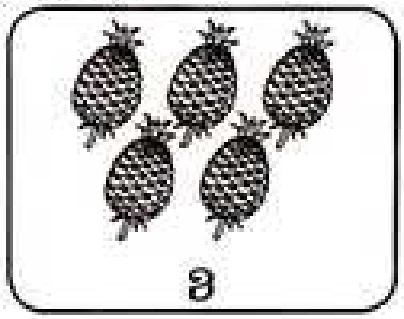

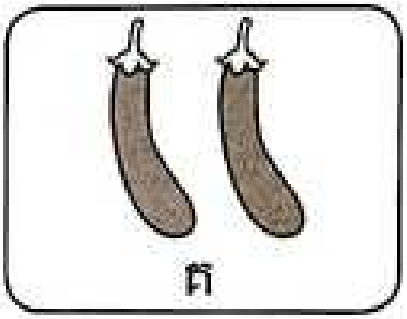

៣. តើរូបណាតិចជាងគេ?

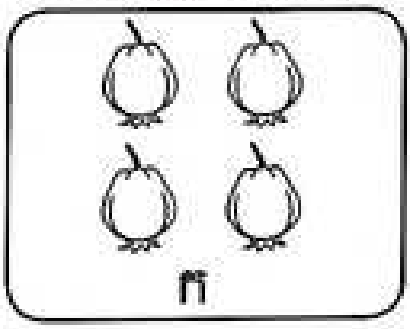

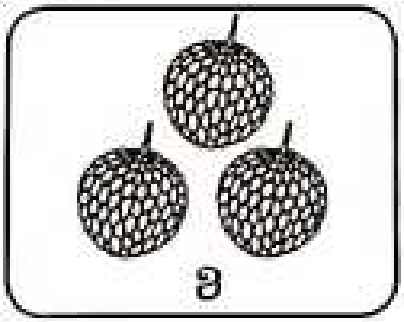

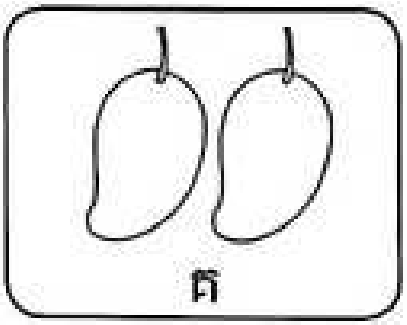

៤. តើកេសណាគ្មានផប?

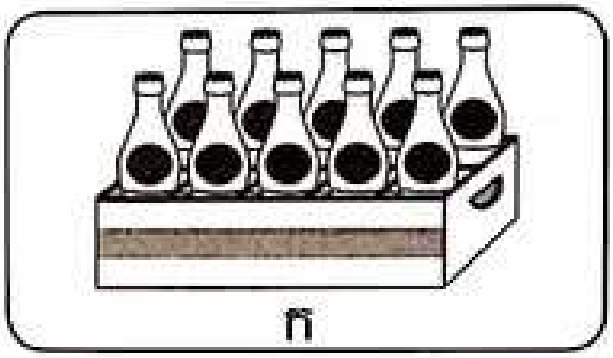

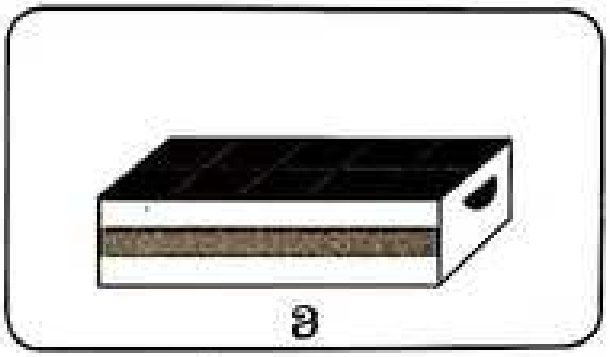

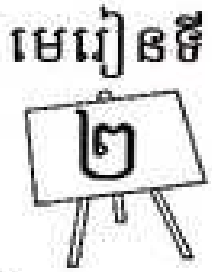

ទីតាំង

ក្នុង ក្រៅ

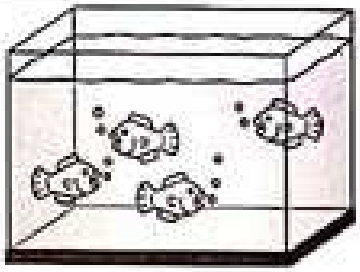

ត្រីនៅក្នុងកែវ

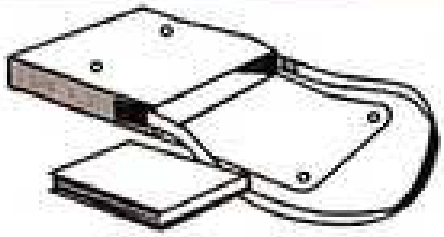

សៀវភៅនៅខាងក្រៅកាបូប

ឆ្វេង កណ្តាល ស្តាំ

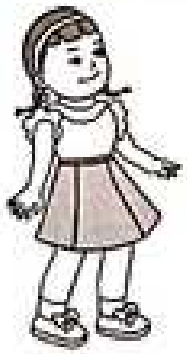

ឆ្វេង

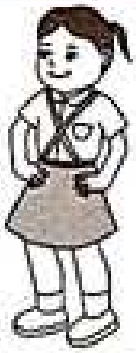

កណ្តាល

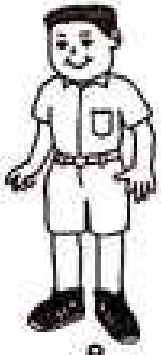

ស្តាំ

មុខ ក្រោយ

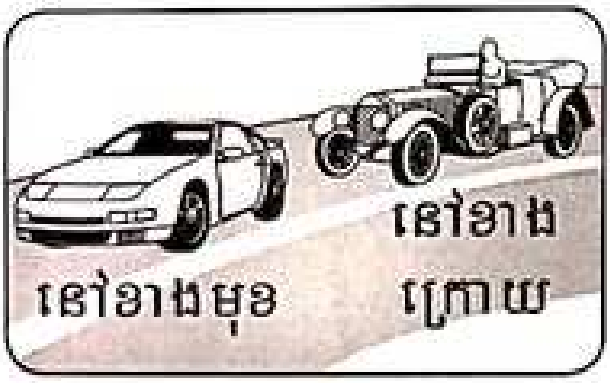

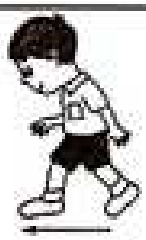

ឈានទៅមុខ

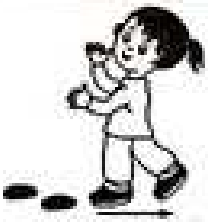

ឈានថយក្រោយ

លំហាត់

ចូរវង់ចម្លើយ

១. តើរូបណានៅក្នុង?

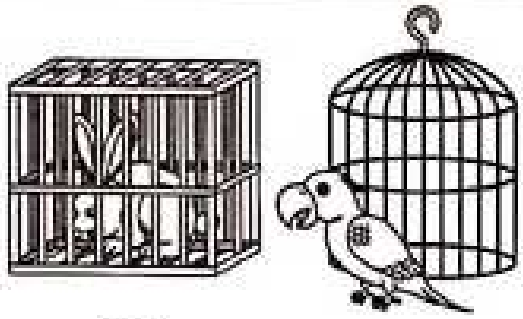

(ក) ខ

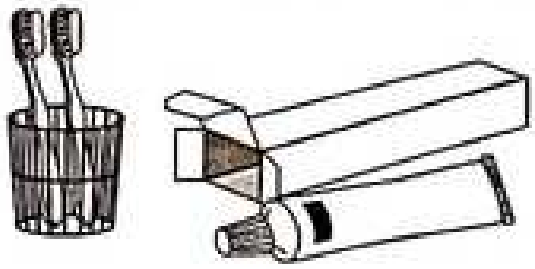

ក ខ

២. តើរូបណានៅក្រៅ?

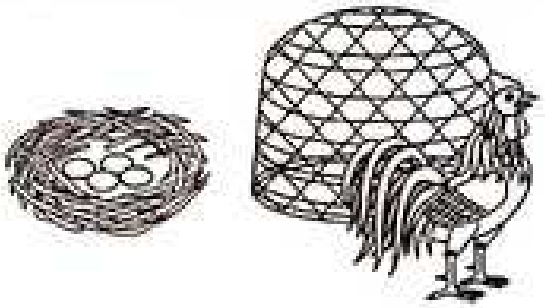

ក ខ

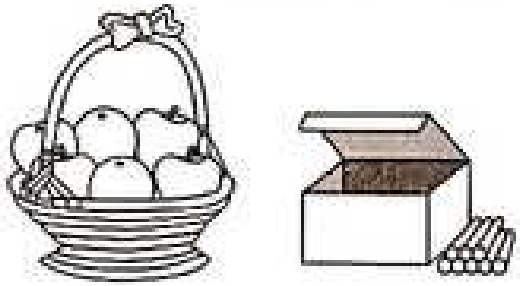

ក ខ

៣. តើរូបណានៅខាងឆ្វេង?

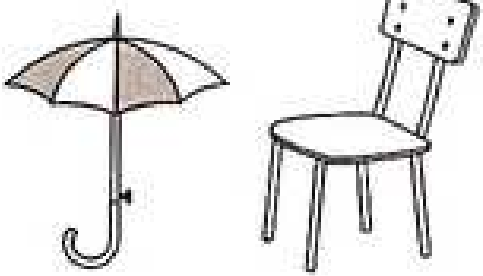

ក ខ

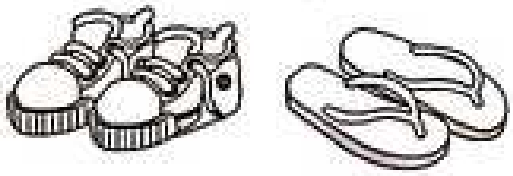

ក ខ

៤. តើរូបណានៅកណ្តាល?

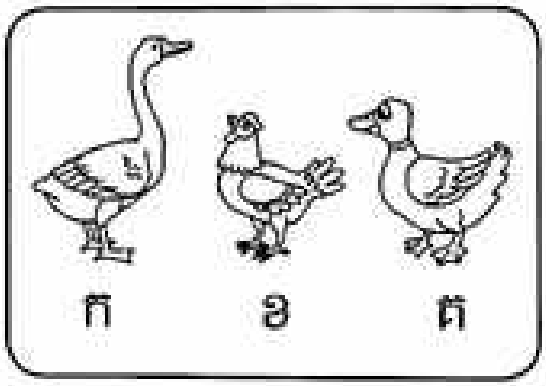

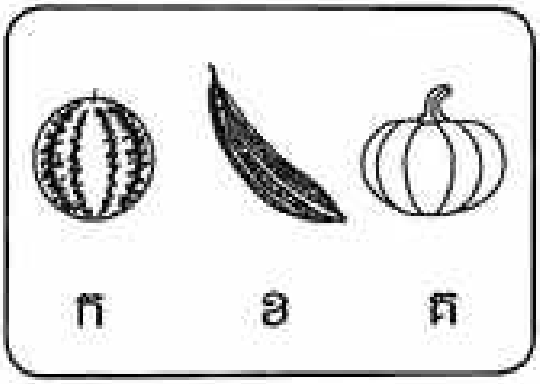

៥. តើរូបណានៅមុខ?

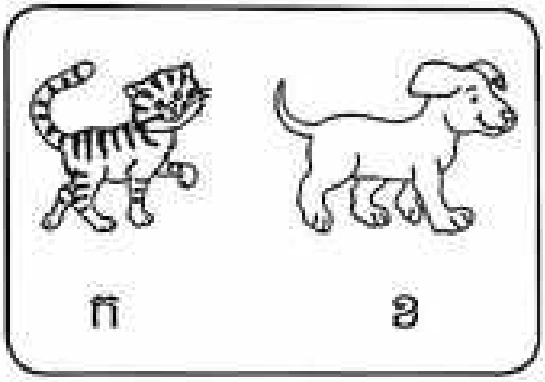

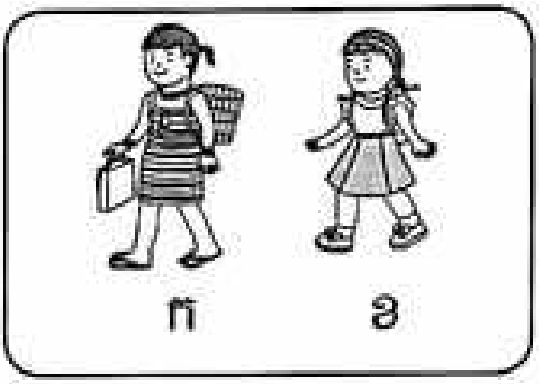

៦. ចូរពិនិត្យរូបរួចឆ្លើយសំណួរ

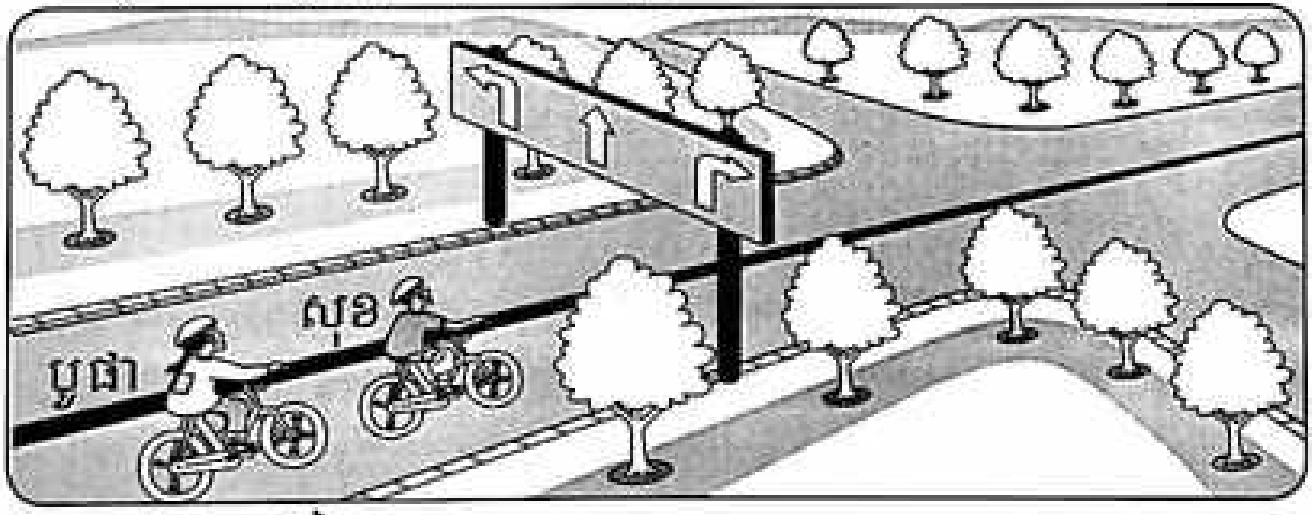

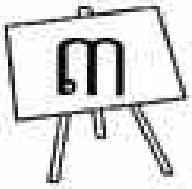

ក. តើ ↱ នេះបត់ទៅខាងណា?

ខ. តើ ↰ នេះបត់ទៅខាងណា?

គ. តើឃ្លីតាជិះកង់ទៅខាងណាសុខ? ហើយសុខជិះកង់ទៅខាងណាឃ្លីតា?

បំនួន ១ ដល់ ៥

បំនួន ១ ២ ៣

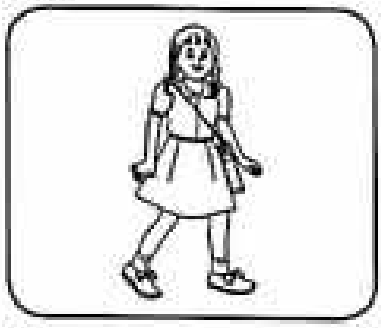
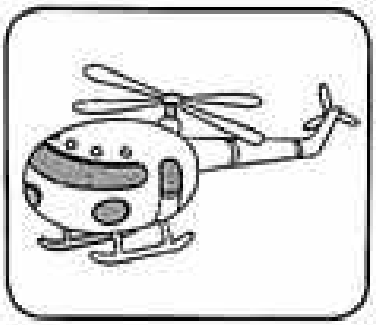
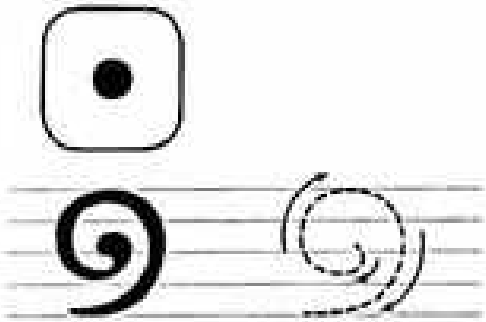

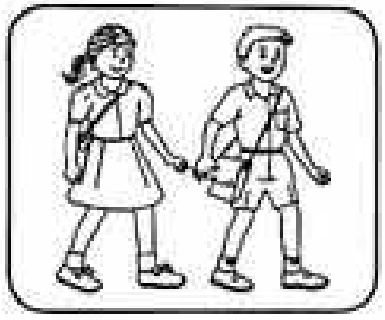
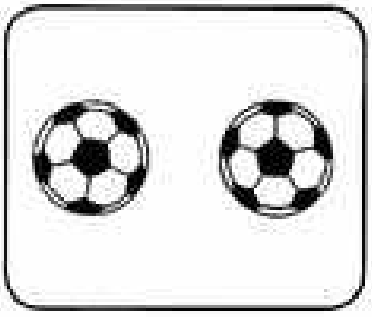
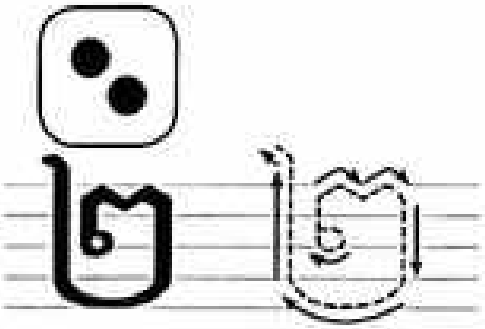

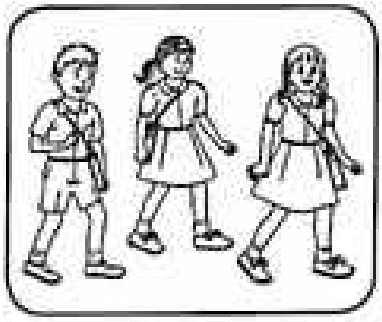
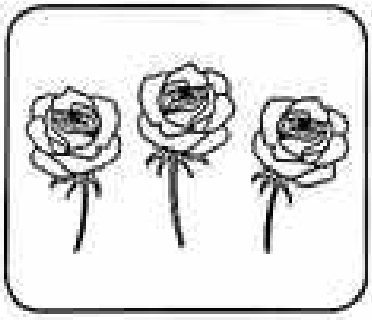
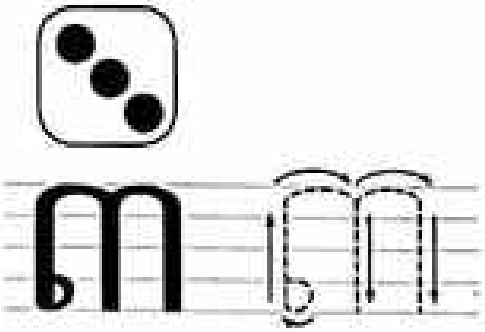

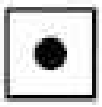
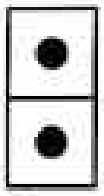
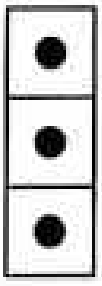
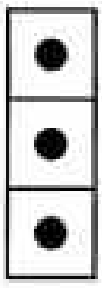
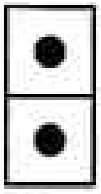
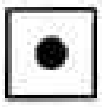

១ ២ ៣ ៣ ២ ១

ᩋᩣᩅᩥᩈᩣᩃᩣ ᩋᩣᩈᩣᩊᩩᩃᩣᩅᩣᩁᩣᩃᩣᩅᩣᩁᩣᩃᩣᩅᩣᩁᩣ

លំហាត់

១. ចូរវង់ចំនួន

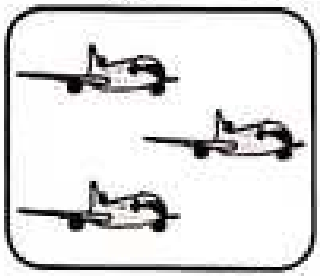

១ ២ ③

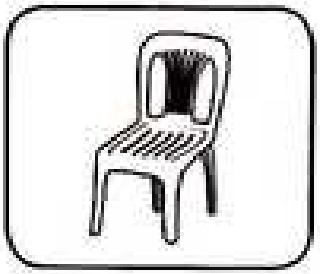

១ ២ ៣

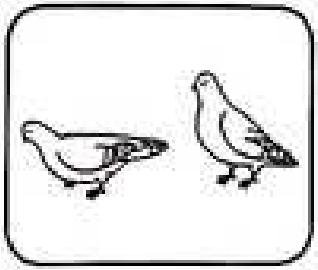

១ ២ ៣

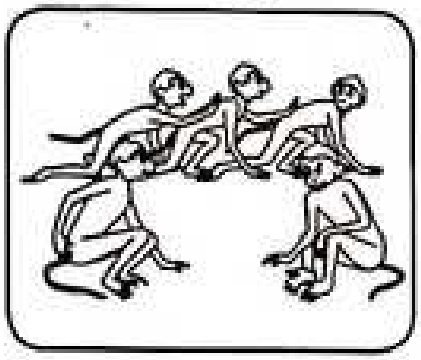

១ ២ ៣ ៤ ៥

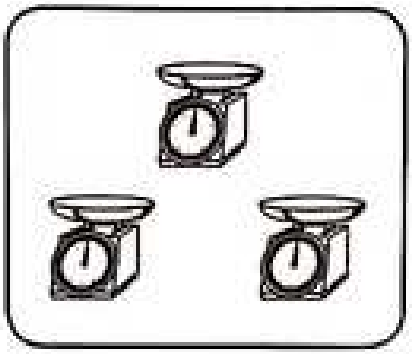

១ ២ ៣ ៤ ៥

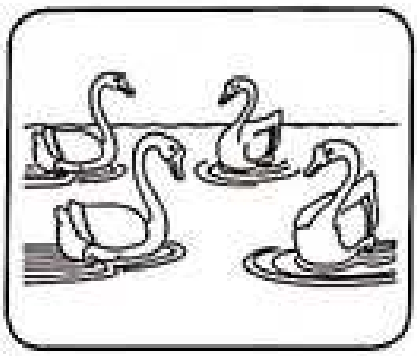

១ ២ ៣ ៤ ៥

២. ចូរសរសេរចំនួន

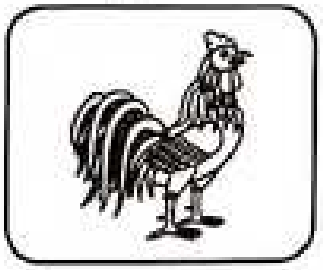

១

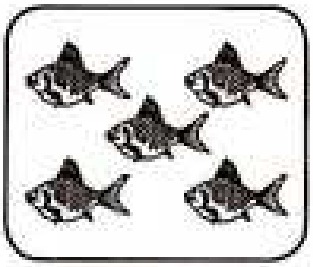

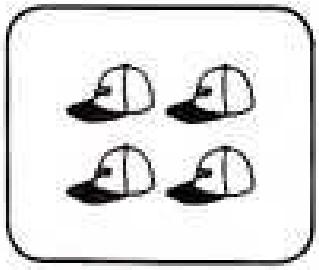

៣. ចូរបំពេញចំនួនរួចអាន

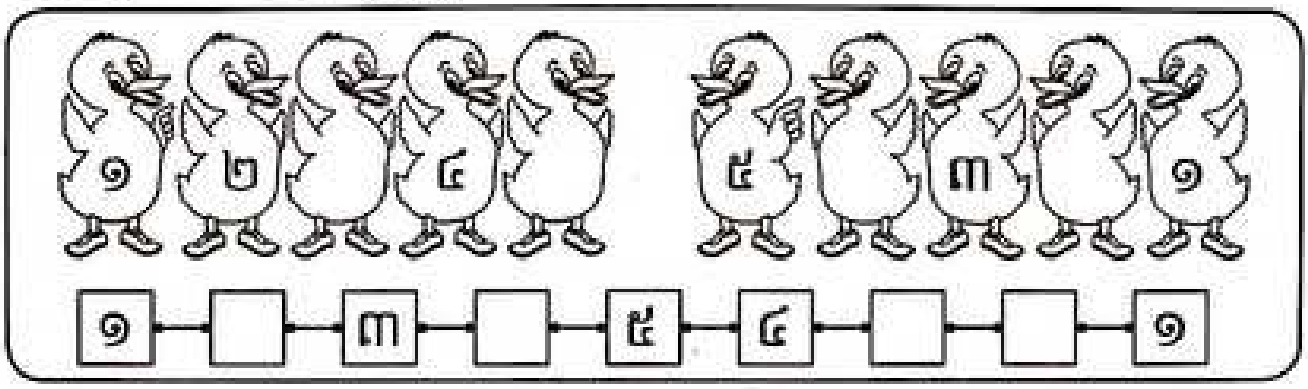

៤. ចូរភ្ជាប់

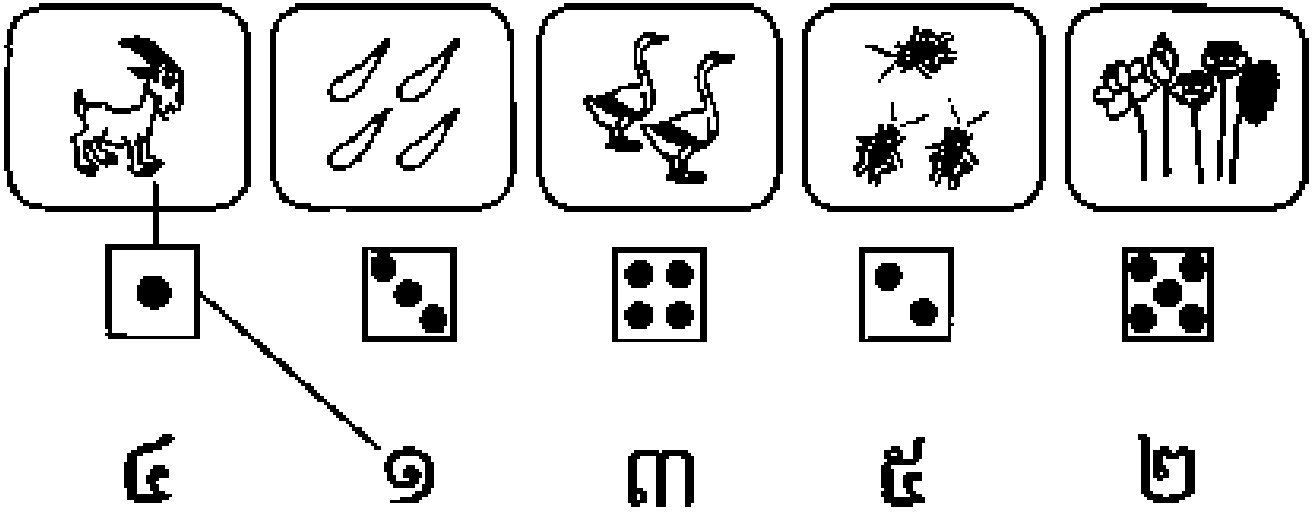

៥. ចូរសរសេរចំនួនតាមរូបខាងក្រោមនេះ

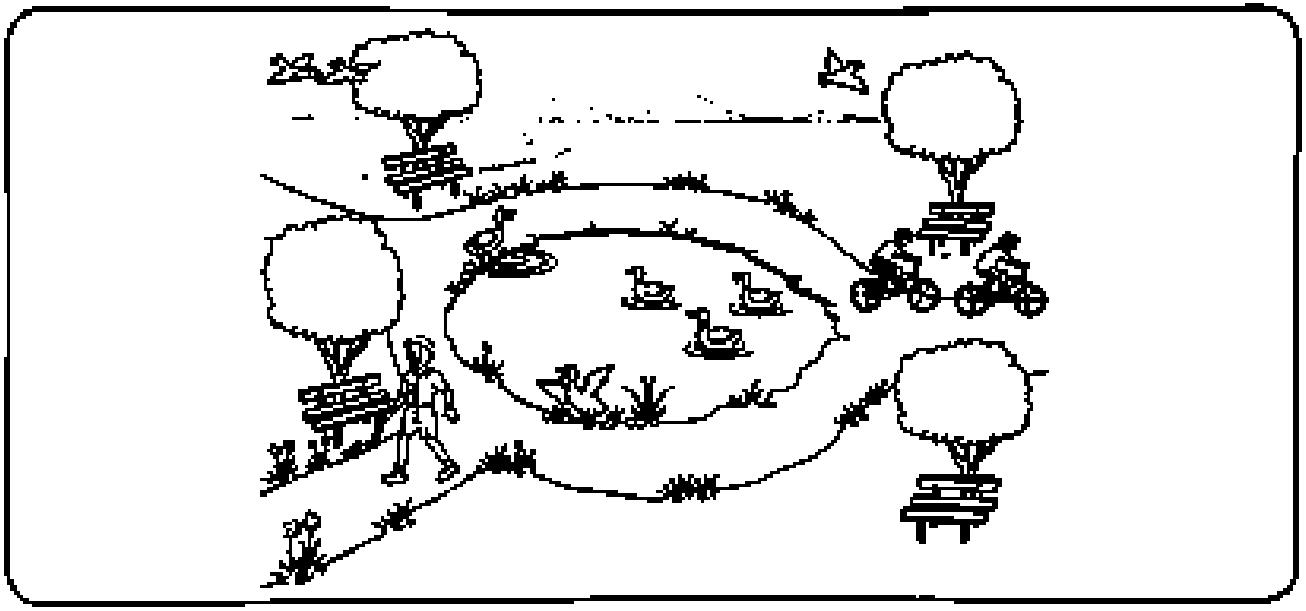

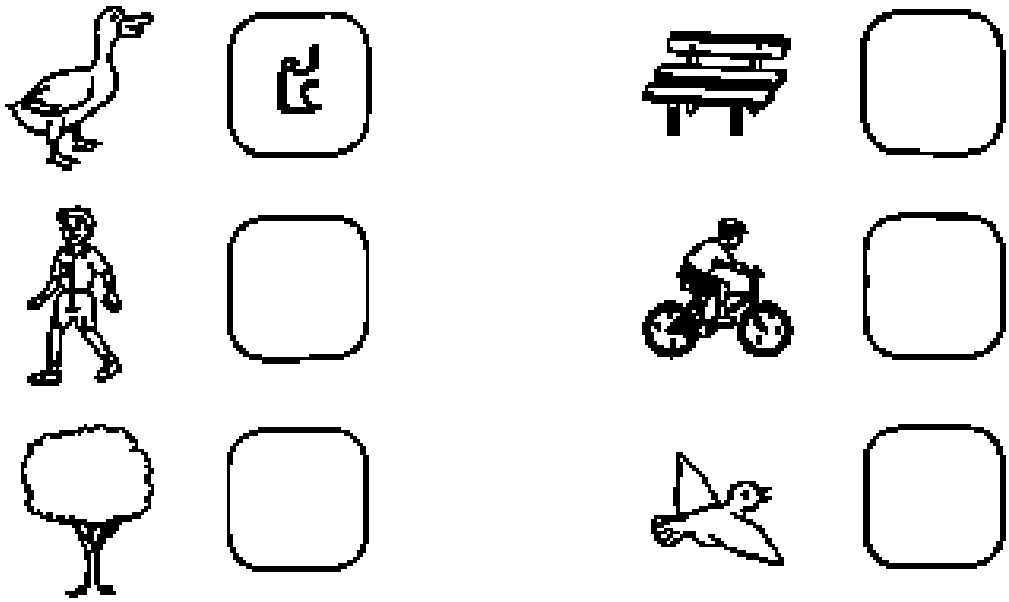

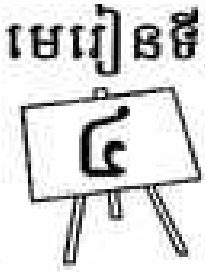

ចំនួន ០ ដល់ ១០

ចំនួន ០

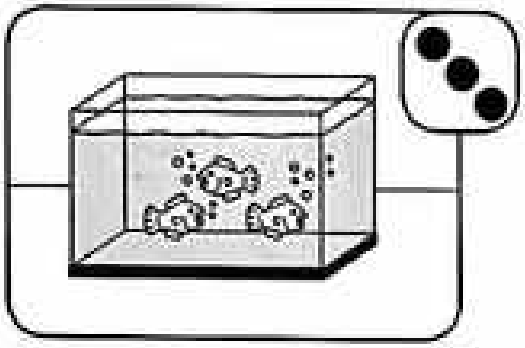

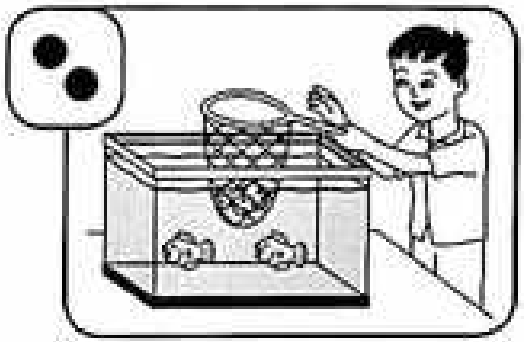

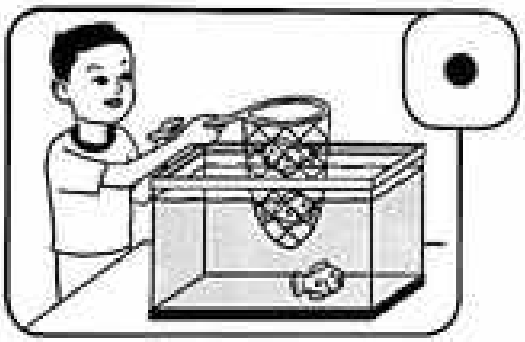

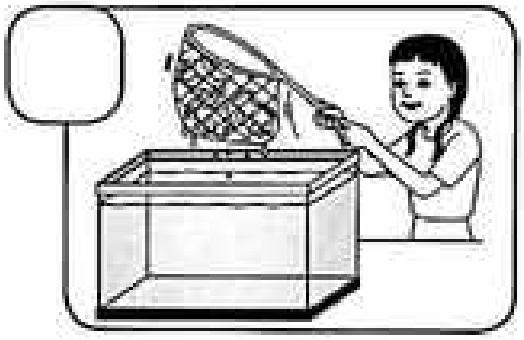

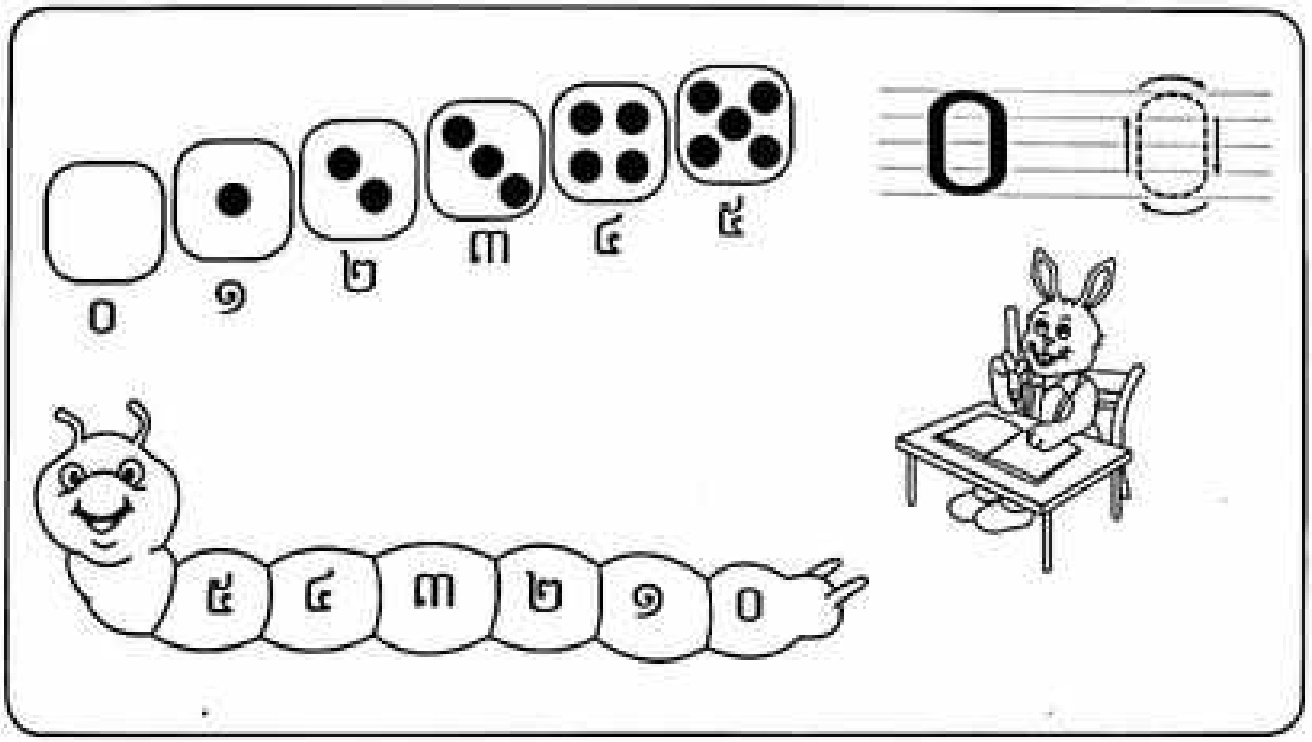

បំនួន ១ ៣ ៨ និង ៥

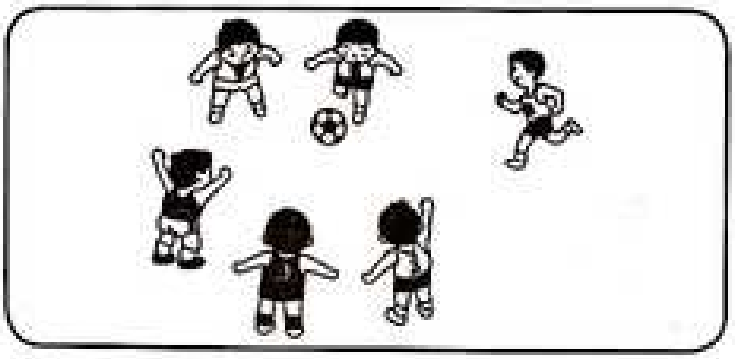

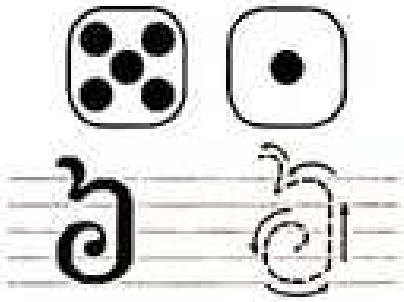

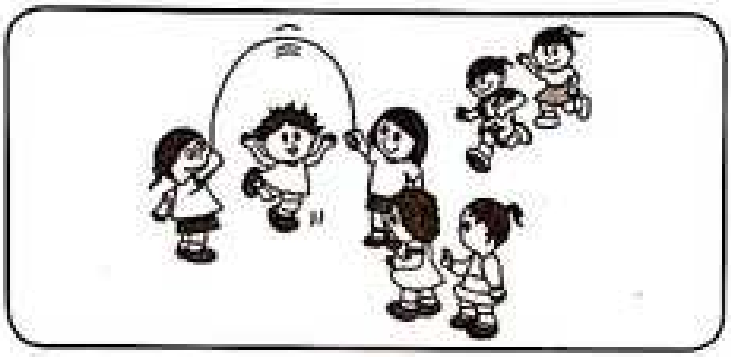

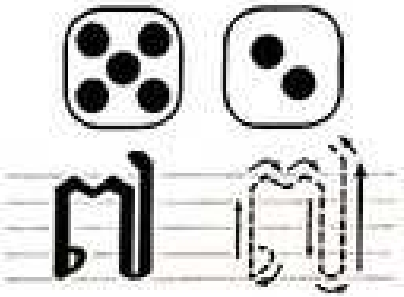

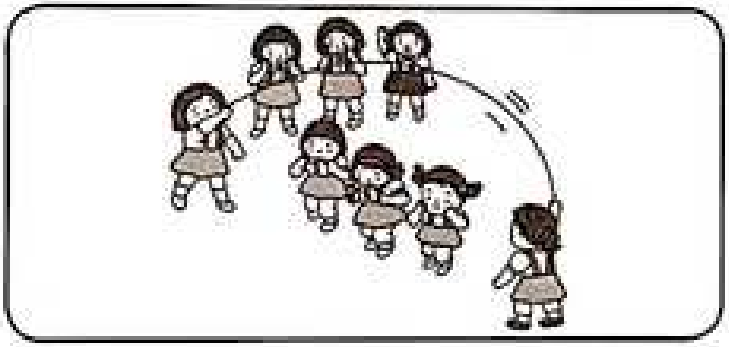

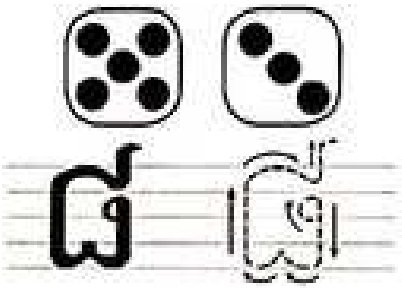

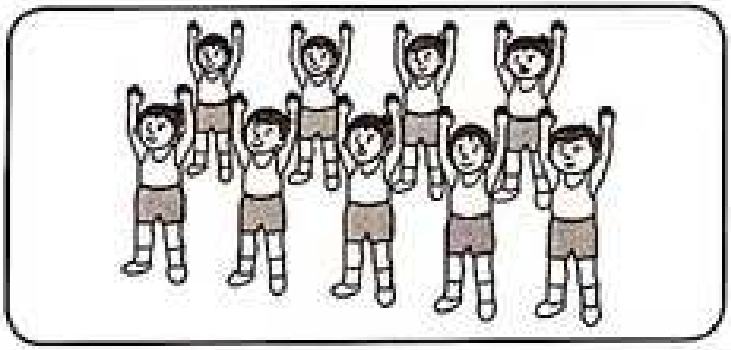

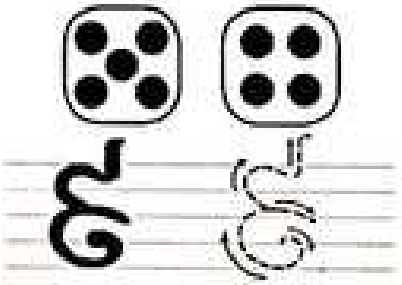

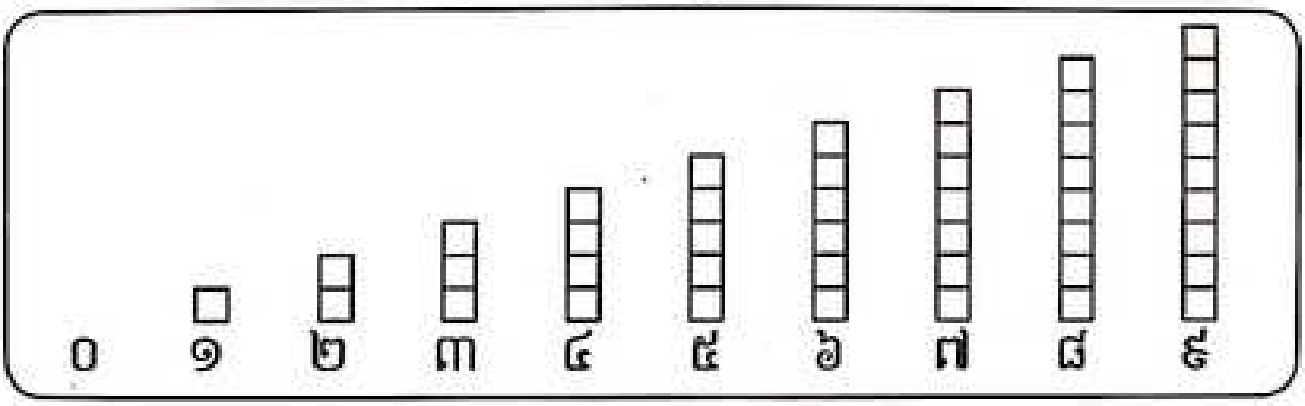

លំហាត់

១. ចូរសរសេរចំនួនក្នុង □

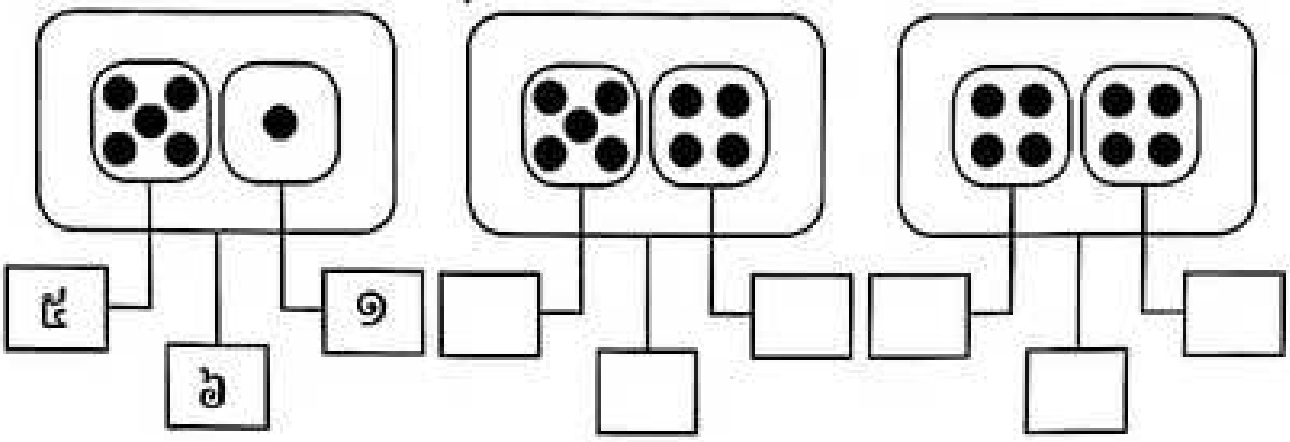

២. ចូររង់ចំនួន

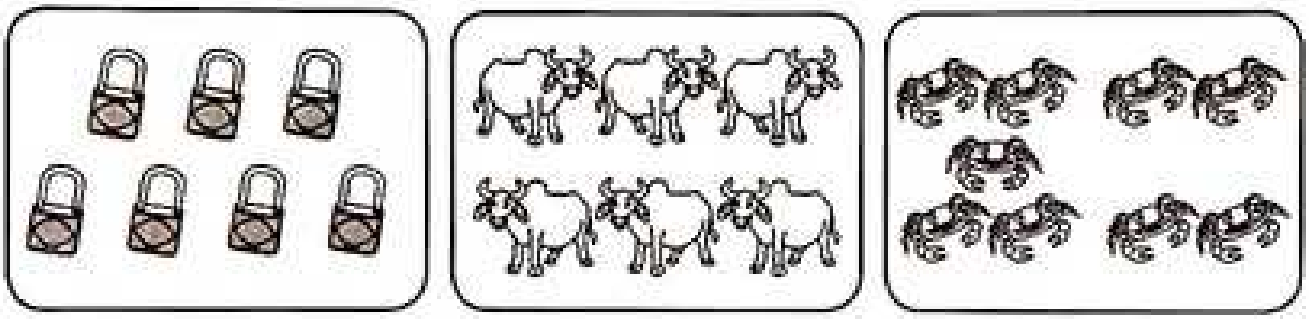

(ក) ៨ ៩ ៦ ៧ ៨ ៧ ៨ ៩

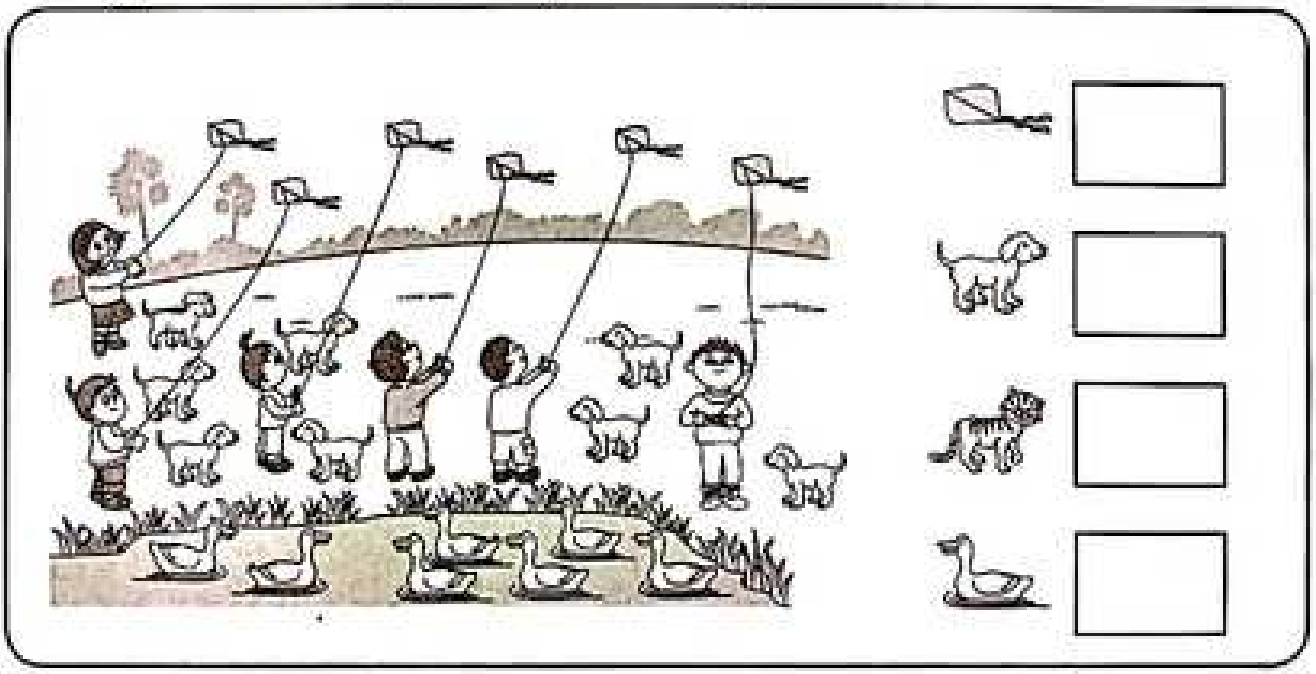

៣. ចូរសរសេរចំនួនតាមរូបខាងក្រោម

លំហាត់សាកល្បងវិញ

១. ចូរធ្វើផង

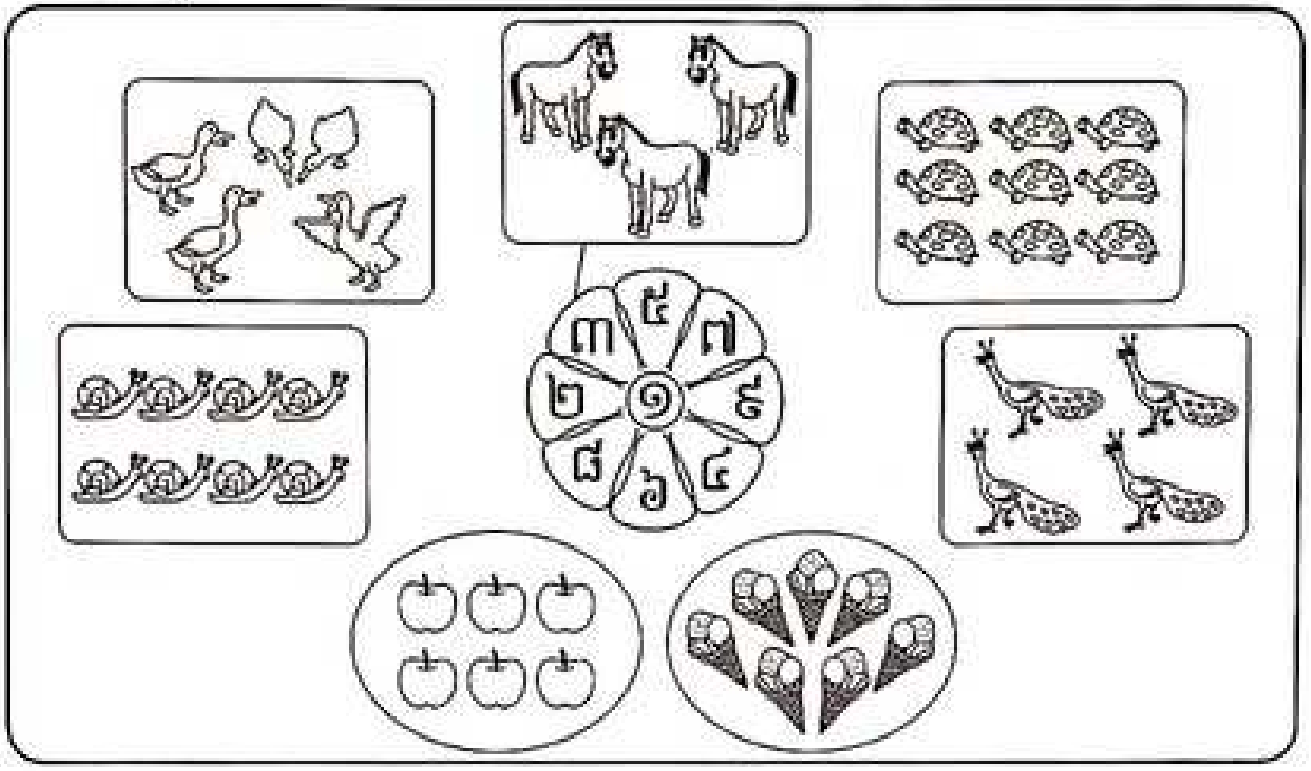

២. ចូរបំពេញចំនួននៅក្នុង □ តាមលំដាប់

០	១		៣		៥
			៣		

	១				៥				
		២				៦			៩

៣. ចូរបំពេញចំនួននៅមុនបន្ទាប់

១ → ២ □ → ៣ □ → ៤

□ → ៧ □ → ៩ □ → ១

□ → □ → ២ □ → □ → □ → ៣

ចំនួន ១០

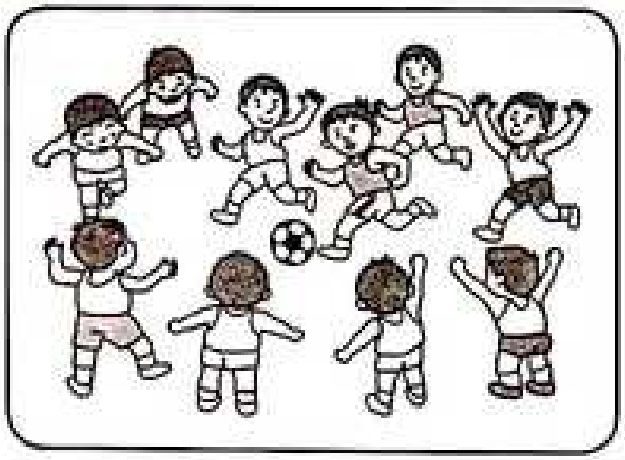

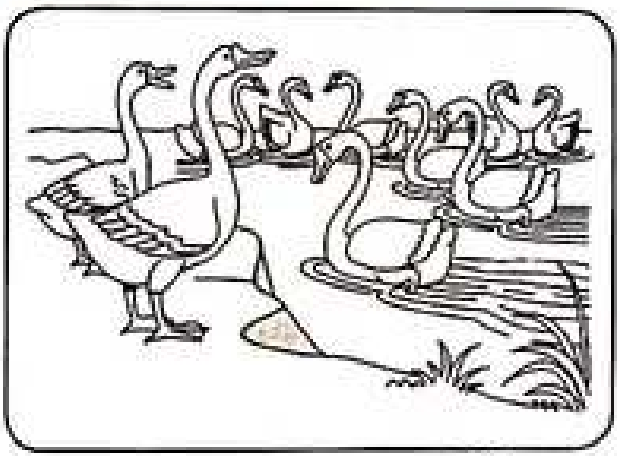

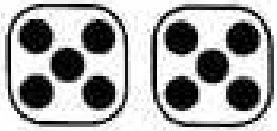

១០

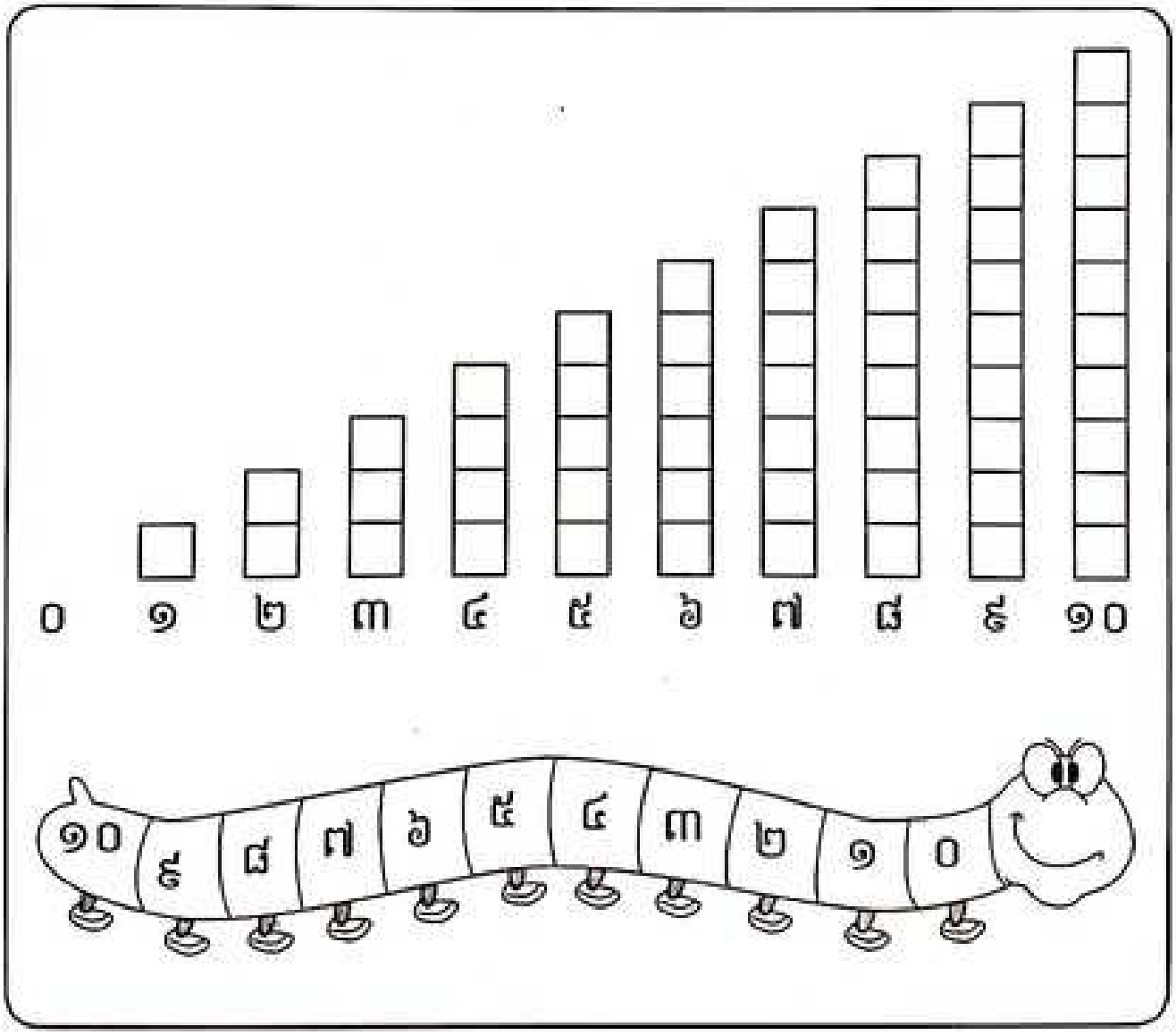

លំហាត់

១. ចូរសរសេរចំនួននៅក្នុងក្រុមនីមួយៗ

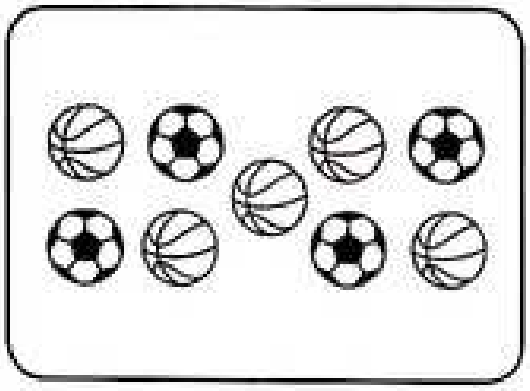

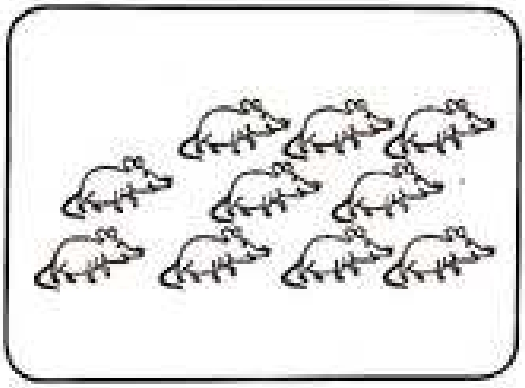

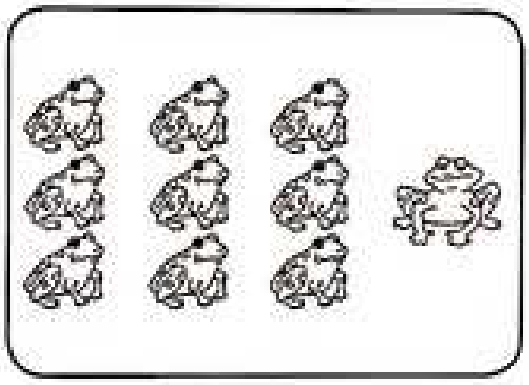

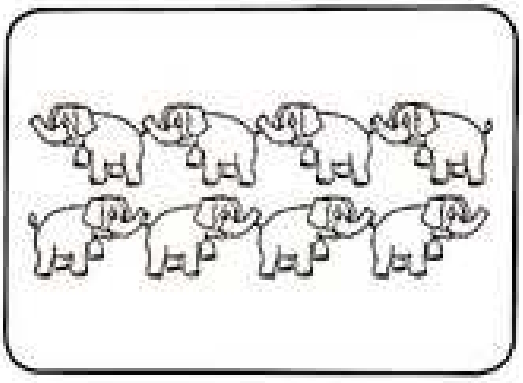

២. ចូរបំពេញចំនួនក្នុង ☐ តាមលំដាប់

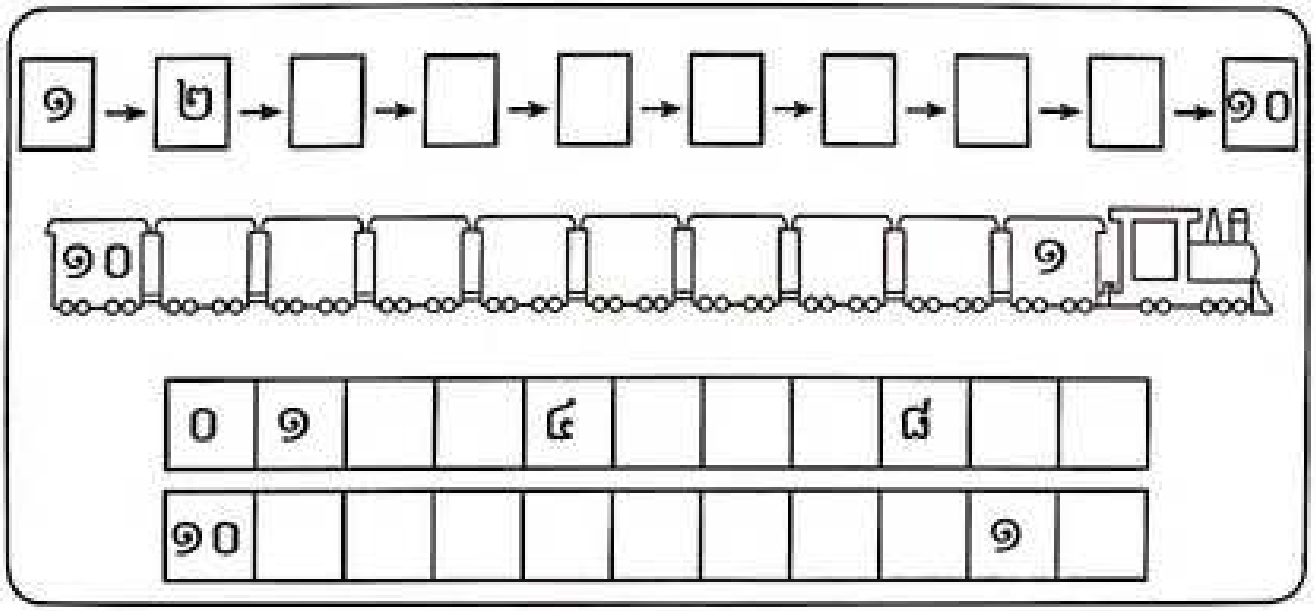

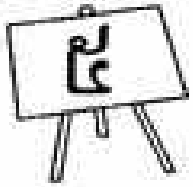

ការប្រៀបធៀបចំនួន

ការប្រៀបធៀបចំនួនដោយប្រើសញ្ញា < > =

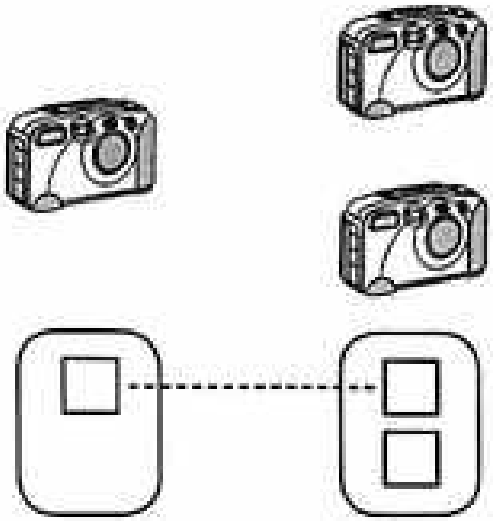

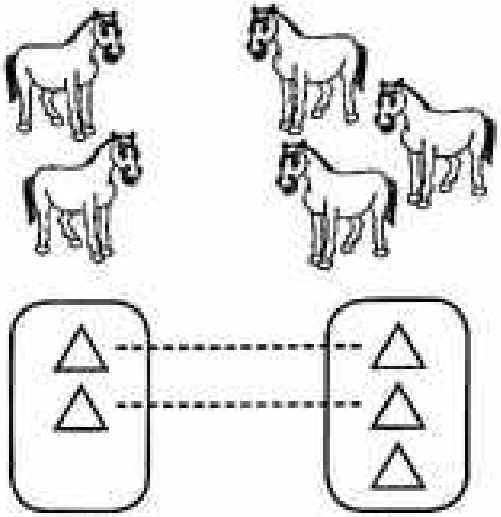

១ < ២

មួយ តូចជាង ពីរ

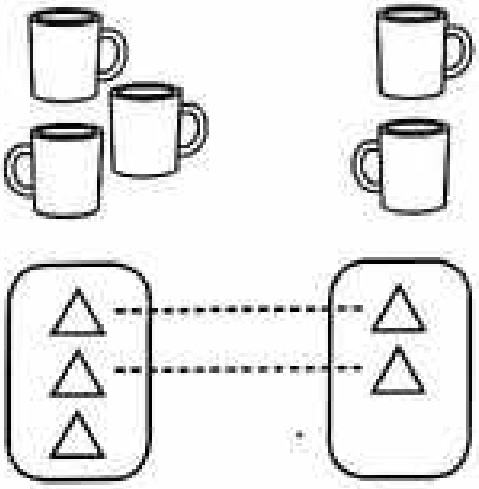

២ < ៣

ពីរ តូចជាង បី

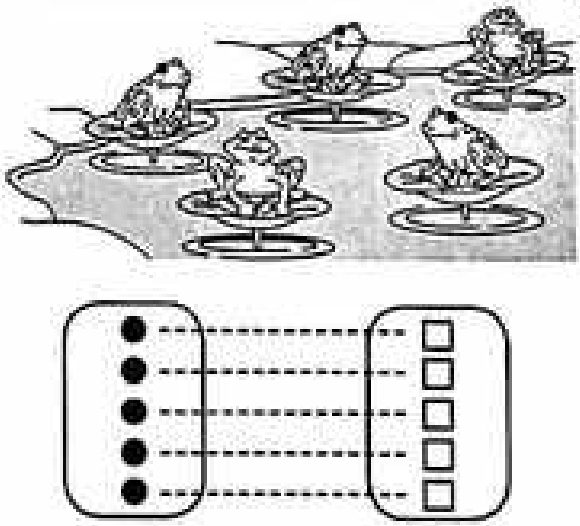

៣ > ២

បី ធំជាង ពីរ

៥ = ៥

ប្រាំ ស្មើនឹង ប្រាំ

លំហាត់

១. ចូរបំពេញចំនួននិងសញ្ញា > < និង =

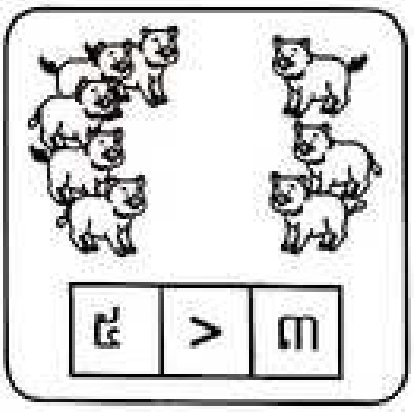

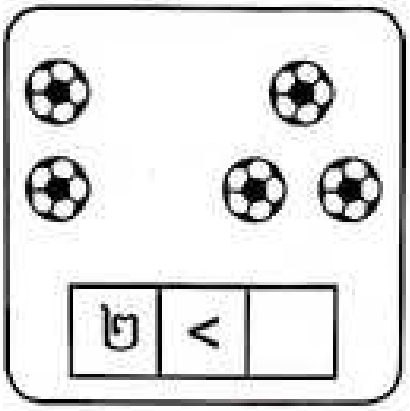

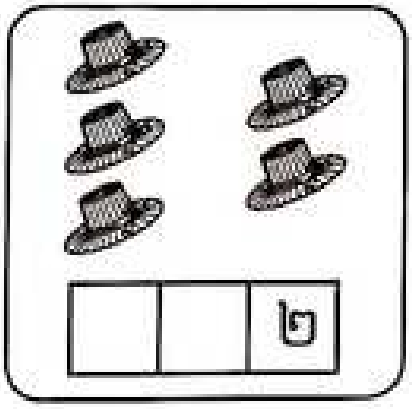

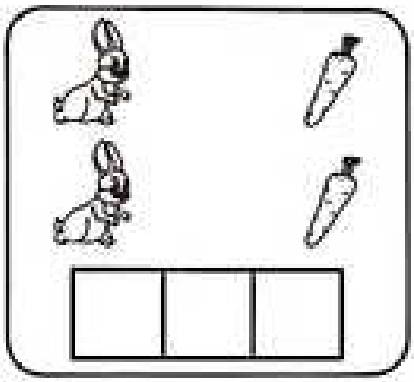

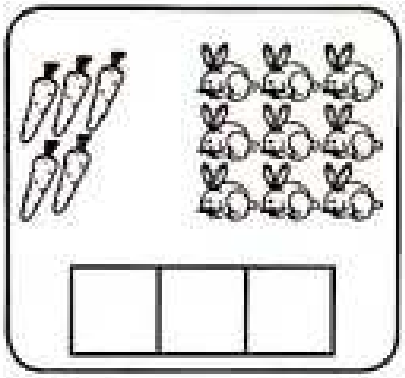

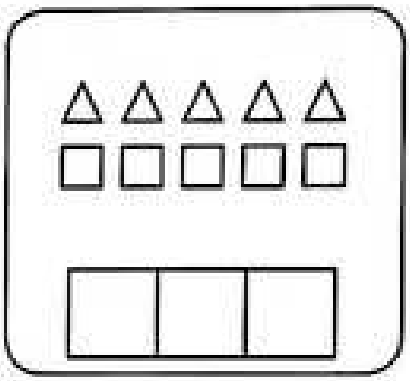

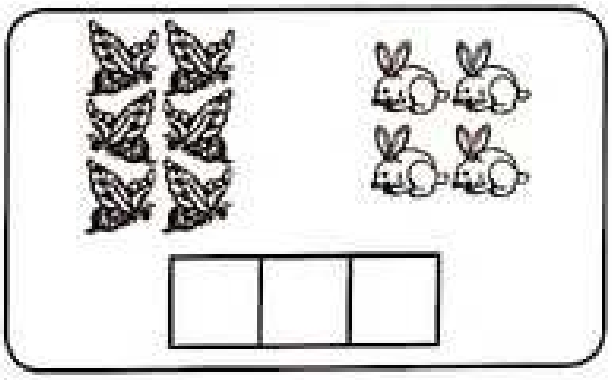

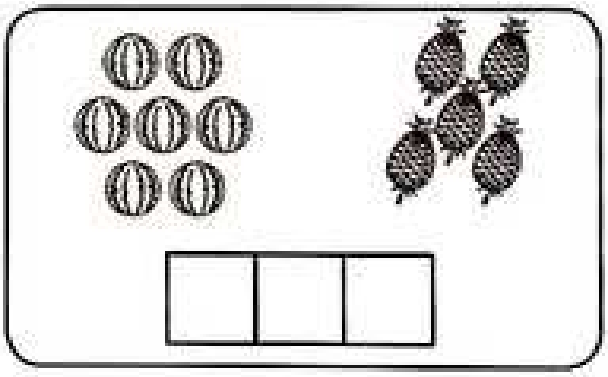

២. ចូរបំពេញសញ្ញា < = និង > ក្នុង □

០	□	០	៥	□	៦	៧	□	៧
៣	□	៧	៩	□	៩	៩	□	៨
១០	□	១០	៨	□	៩	៩	□	១០

ការរៀបលំដាប់ចំនួន

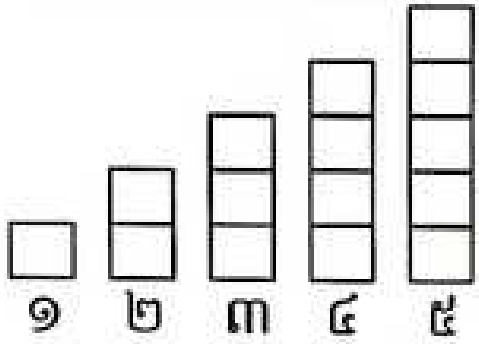

លំដាប់ពីតូចទៅធំ

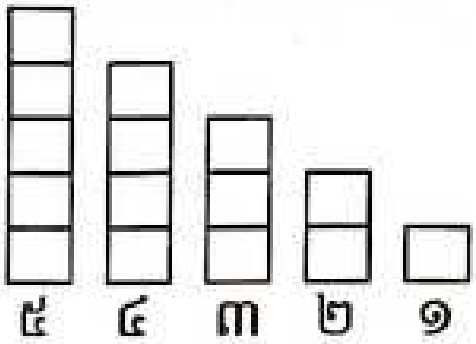

លំដាប់ពីធំទៅតូច

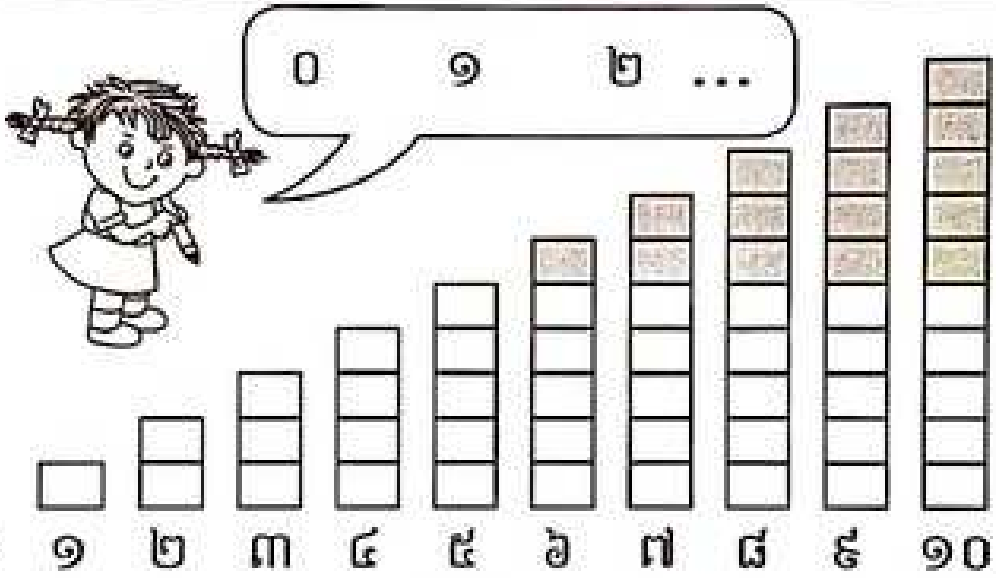

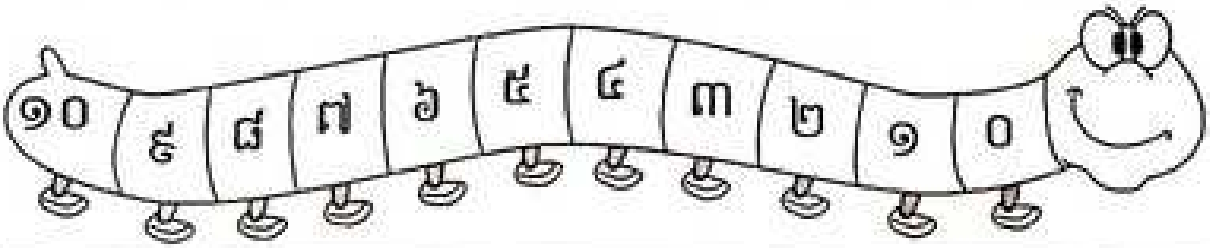

លំនាំគ្រូ

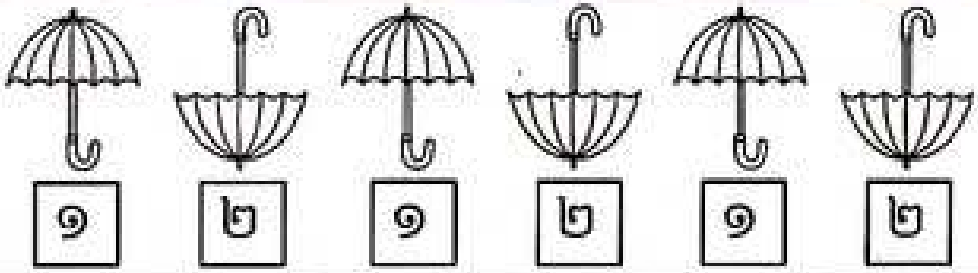

លំហាត់

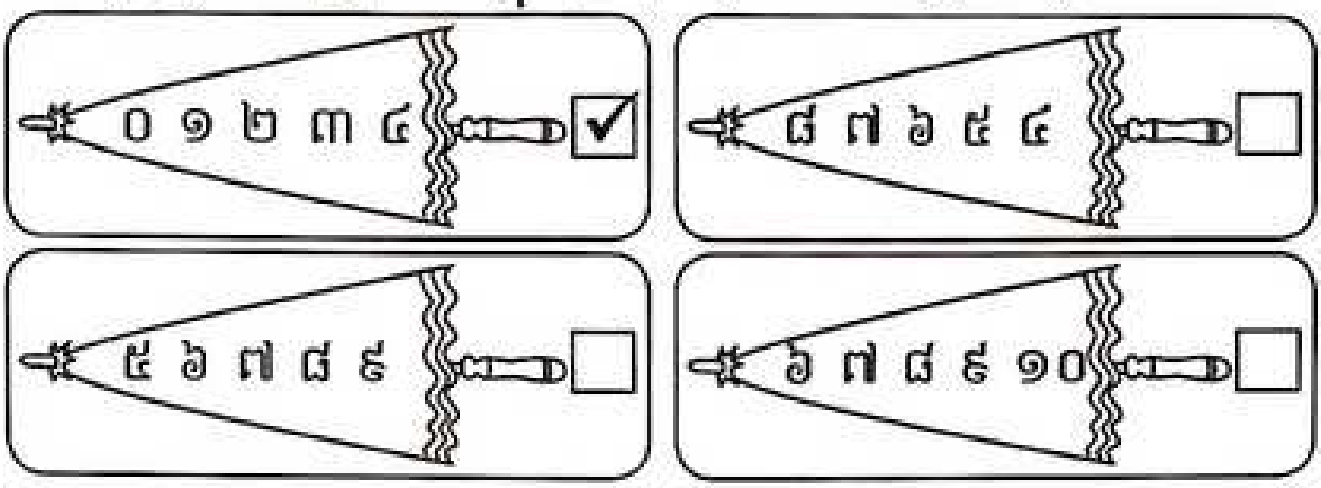

១. ចូរគូសសញ្ញា ✓ ក្នុង ☐ ចំនួនដែលរៀបពីតូចទៅធំ

២. ចូរបំពេញចំនួនក្នុង ☐ តាមលំដាប់

០		២		៤	

១០		៨				

៣. ចូររៀបលំដាប់ចំនួនពីតូចទៅធំនិងច្រាសមកវិញ

ក. ០ ២ ៤ ៣ ខ. ១០ ៨ ៦ ៩ ៧

គ. ០ ៦ ៤ ៨ ២ ឃ. ១ ៥ ៣ ៧ ៩

៤. ចូរបំពេញចំនួនតាមលំនាំគំរូ

ក. ☐ △ ☐ △ ☐ △ ☐ △

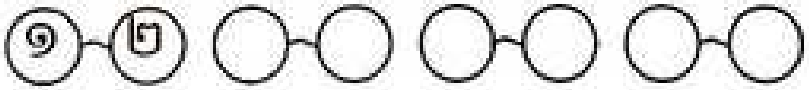

ខ.

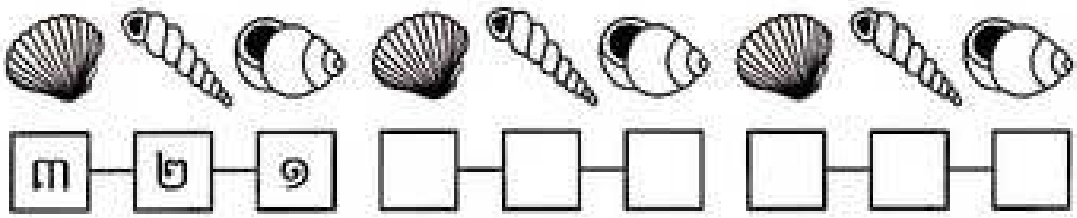

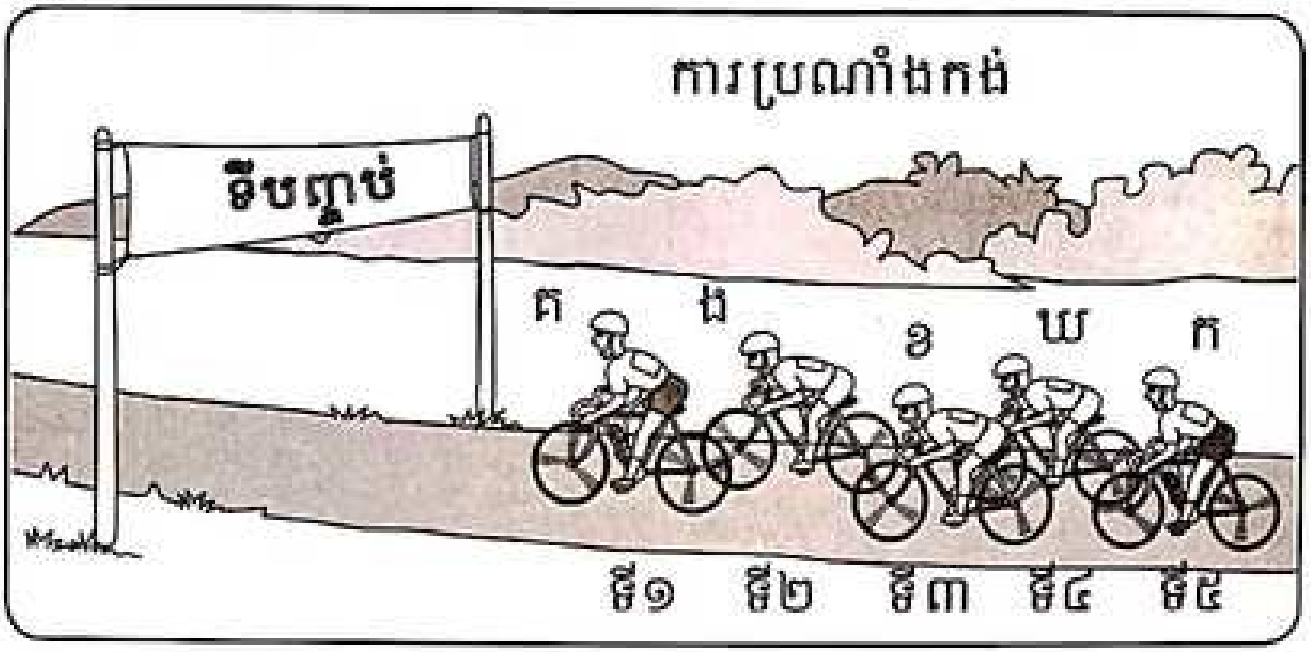

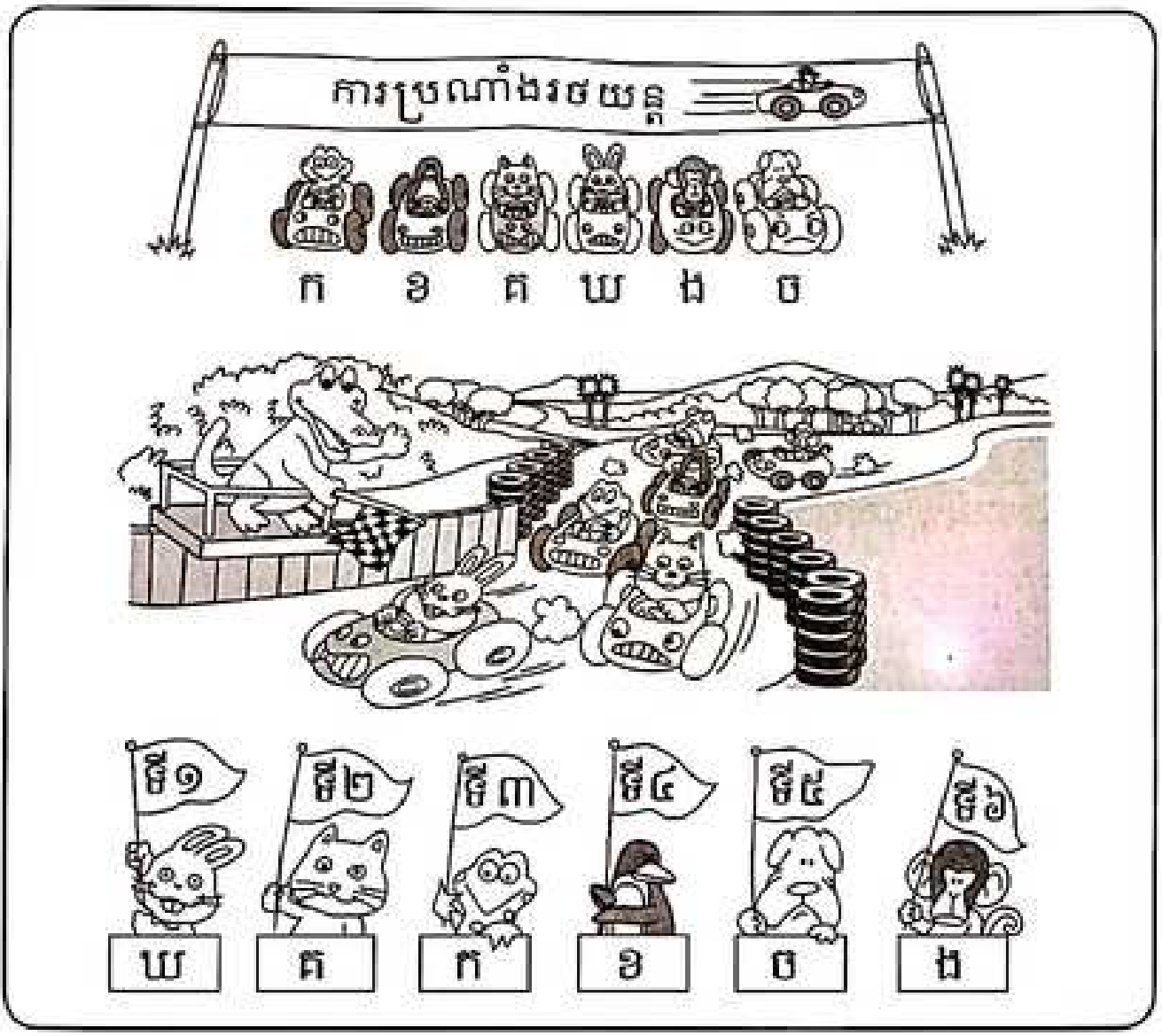

ការប្រណាំងកង់
ទីបញ្ចប់
គ ង ខ យ ក
ទី១ ទី២ ទី៣ ទី៤ ទី៥

ការប្រណាំងរថយន្ត
ក ខ គ យ ង ច
ទី១ ទី២ ទី៣ ទី៤ ទី៥ ទី៦
យ ត ក ខ ច ង

លំហាត់

១. ចូរសរសេរលំដាប់ទីបន្តបន្ទាប់ខ្នា

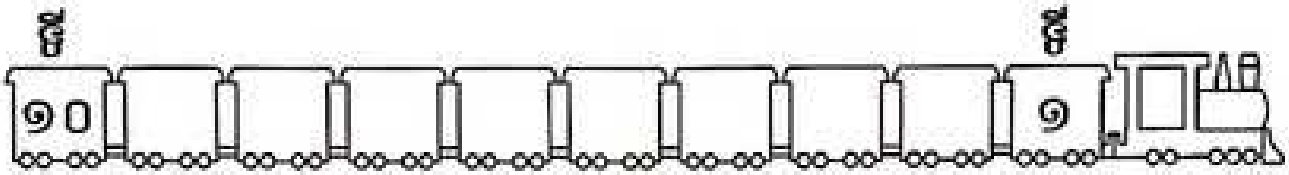

២. ចូរសង្កេតមើលរូបប្រណាំងកង់

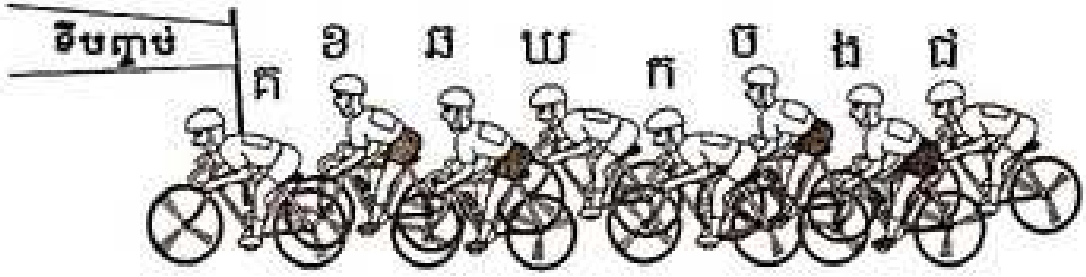

- តើ ក នៅលំដាប់ទីប៉ុន្មាន?
- តើ ឃ នៅលំដាប់ទីប៉ុន្មាន?
- តើ ជ នៅលំដាប់ទីប៉ុន្មាន?
- តើ ឆ នៅលំដាប់ទីប៉ុន្មាន?

៣. ចូរសង្កេតរូប : ក នៅទី ១

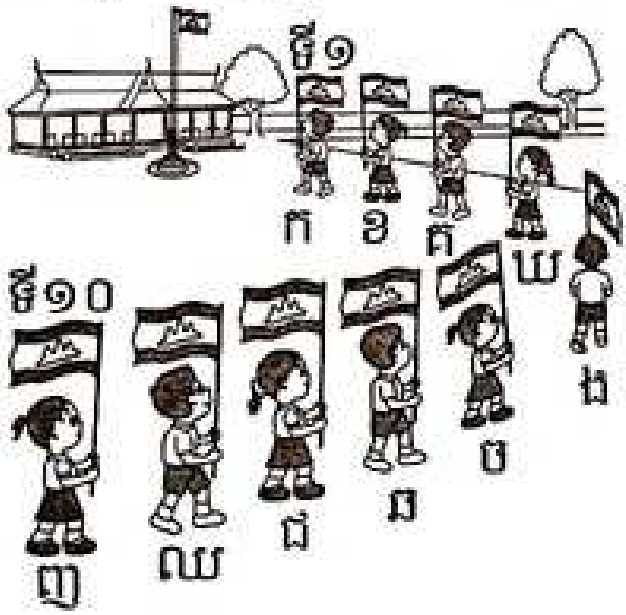

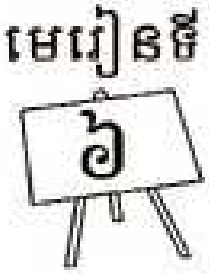

- តើអ្នកណានៅទី ៤ ?
- តើអ្នកណានៅទី ៥ ?
- តើអ្នកណានៅទី ៧ ?
- តើអ្នកណានៅទី ១០ ?

វិធីបូកនិងវិធីដក

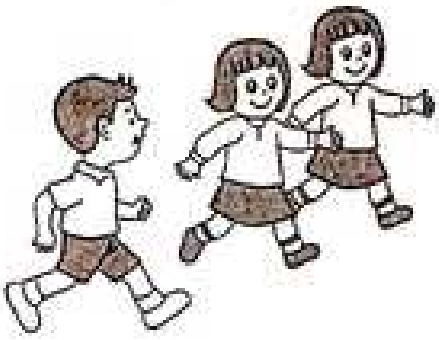

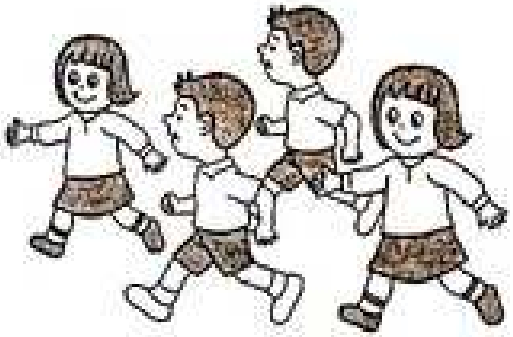

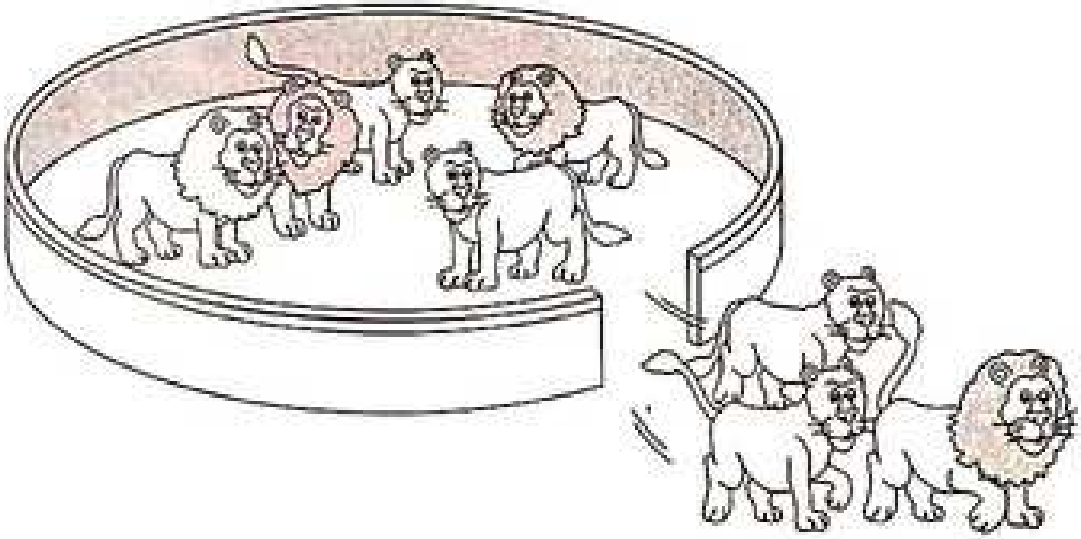

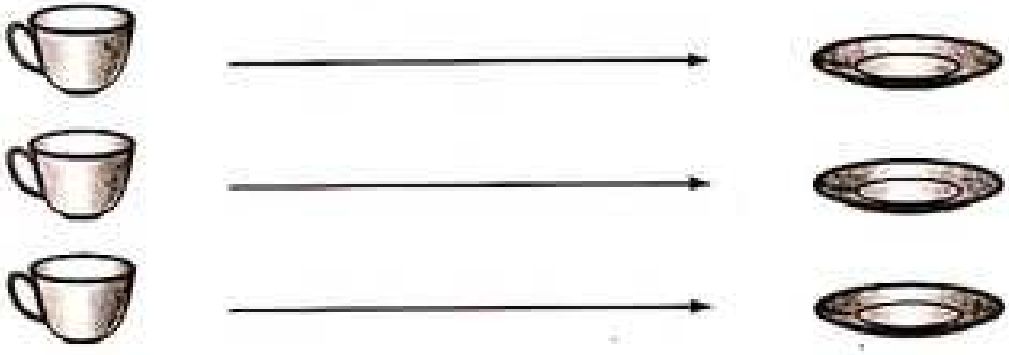

១ ១ ១

ចូរបំពេញចំនួនក្នុង ☐ ខាងក្រោម

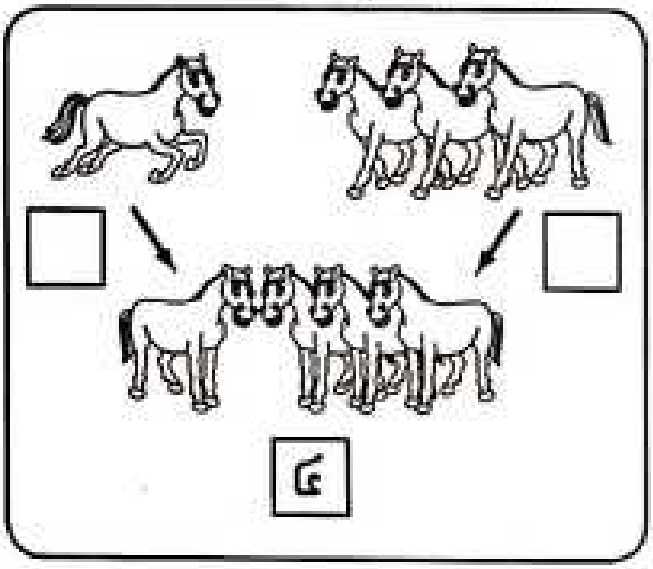

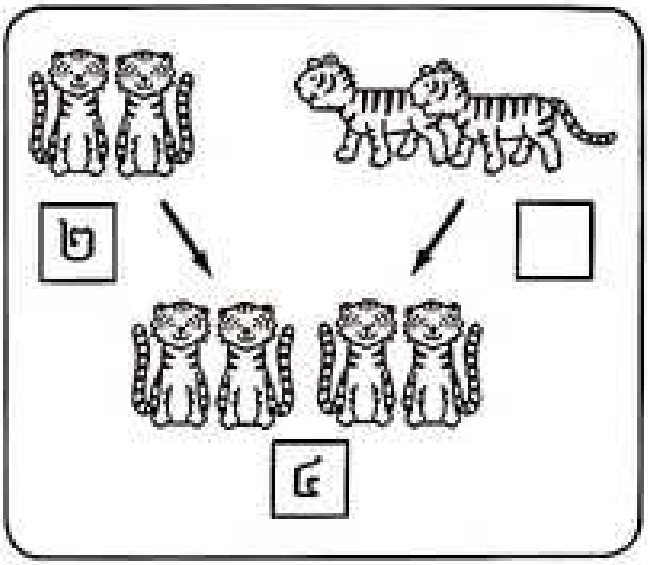

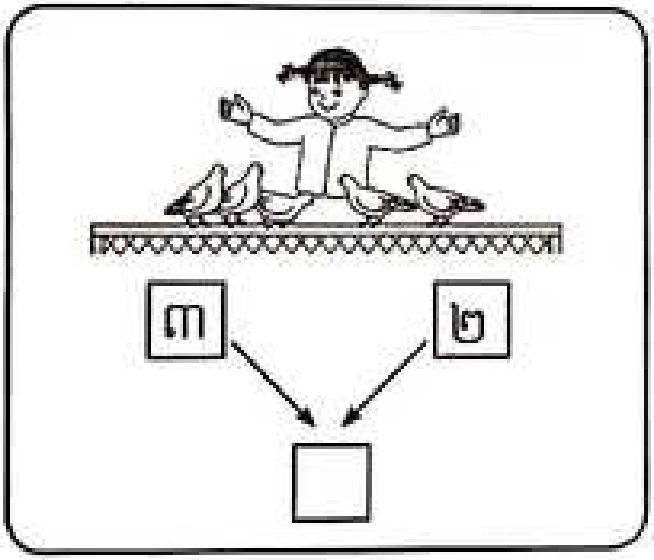

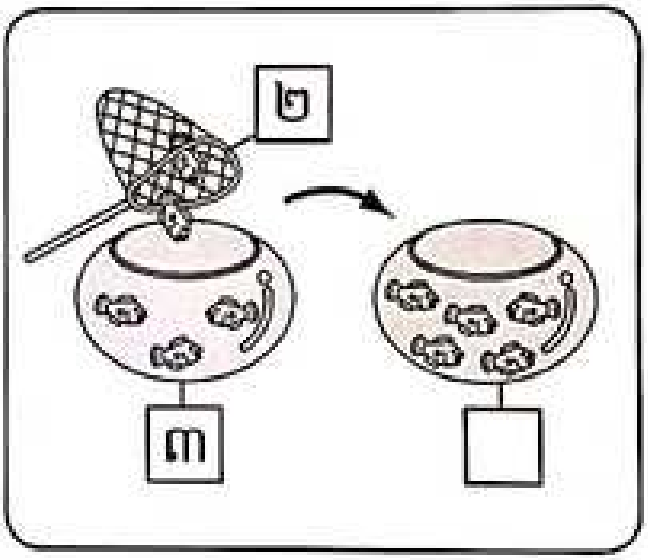

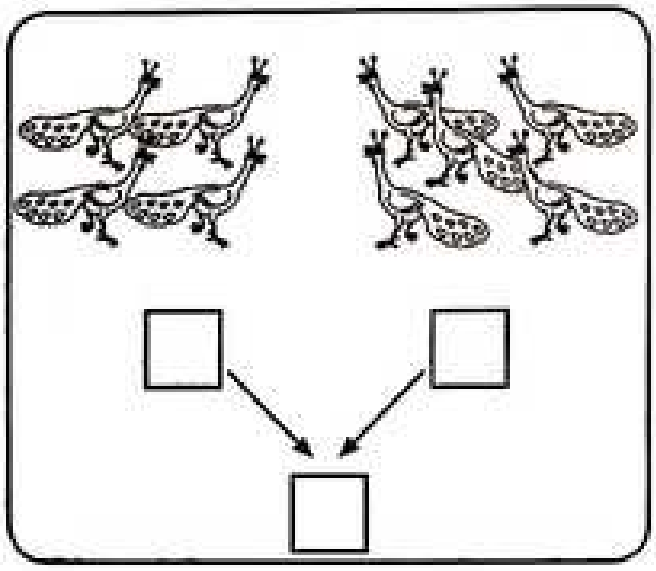

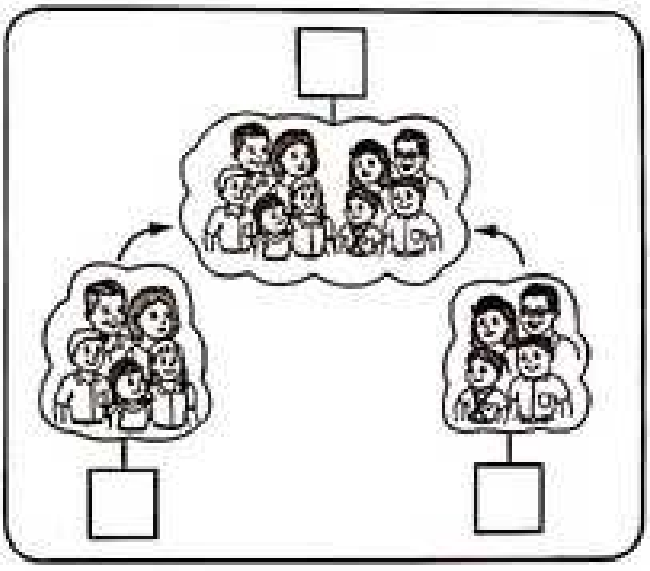

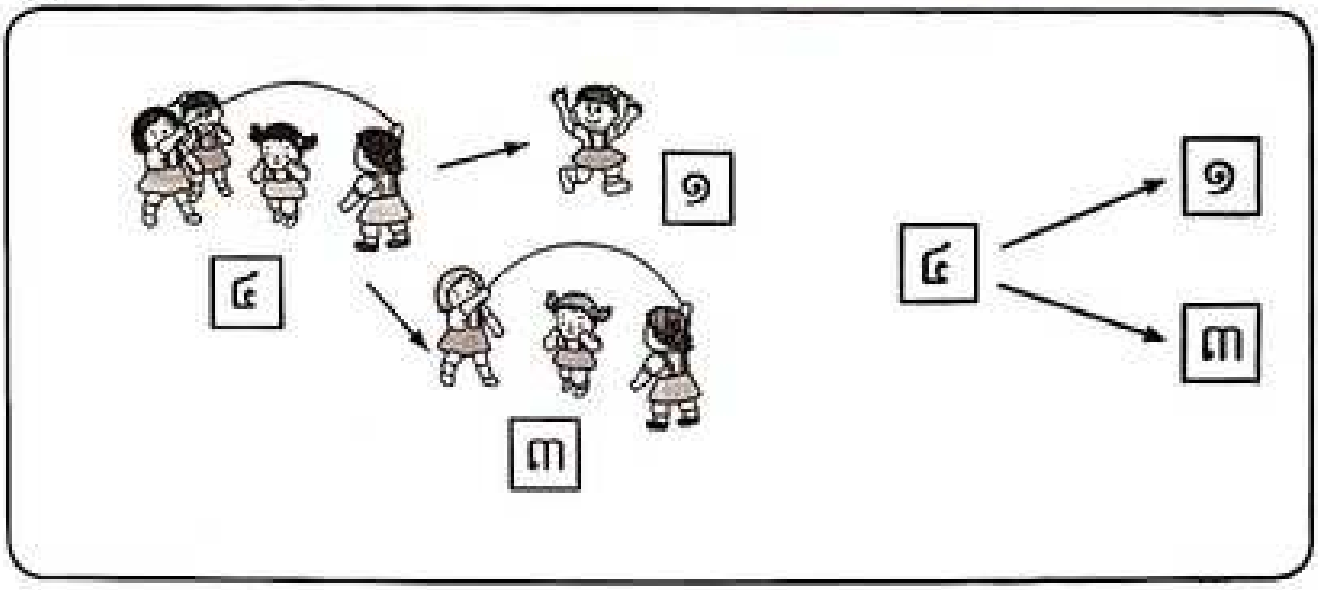
๔
๑
๓
๔
๑
๓

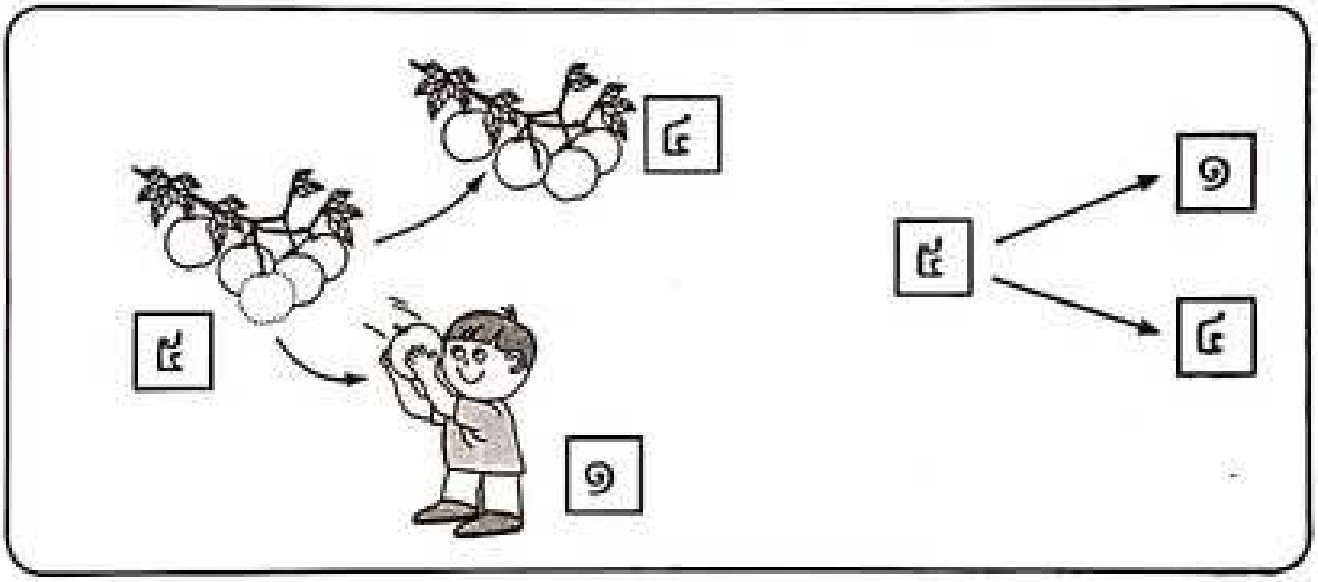
๔
๕
๑
๕
๑
๔

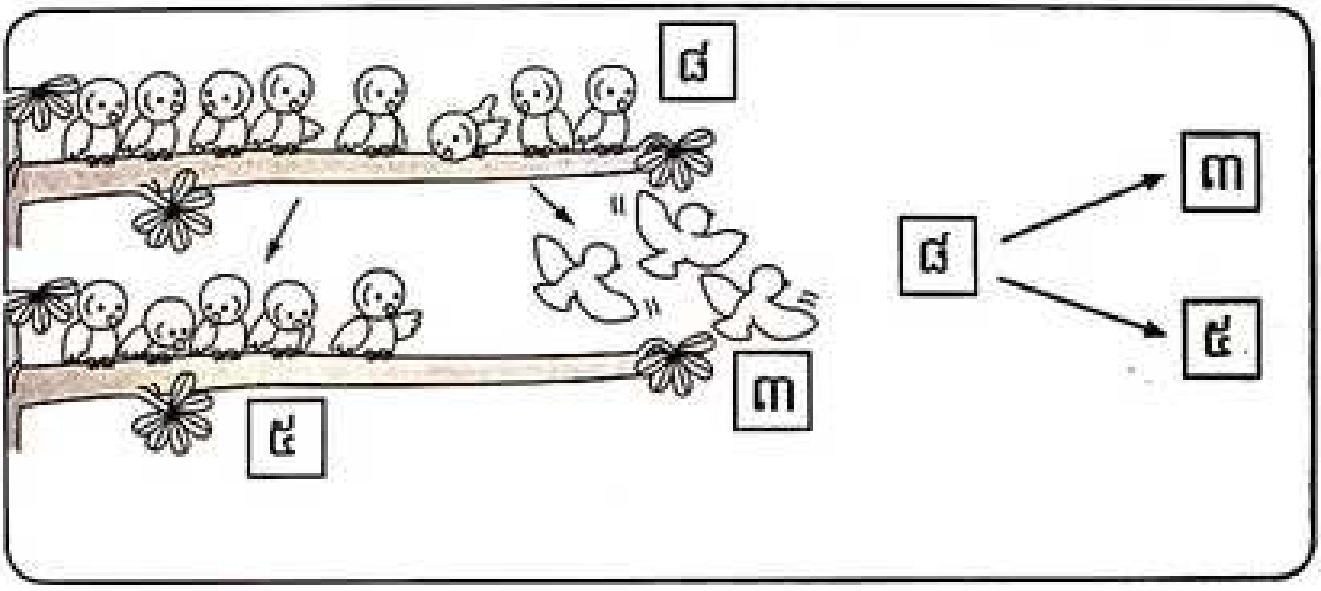
๘
๕
๓
๘
๓
๕

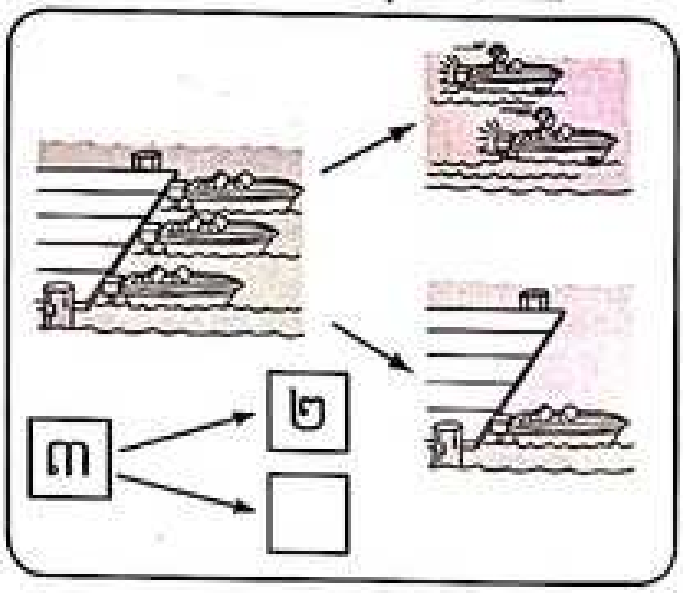

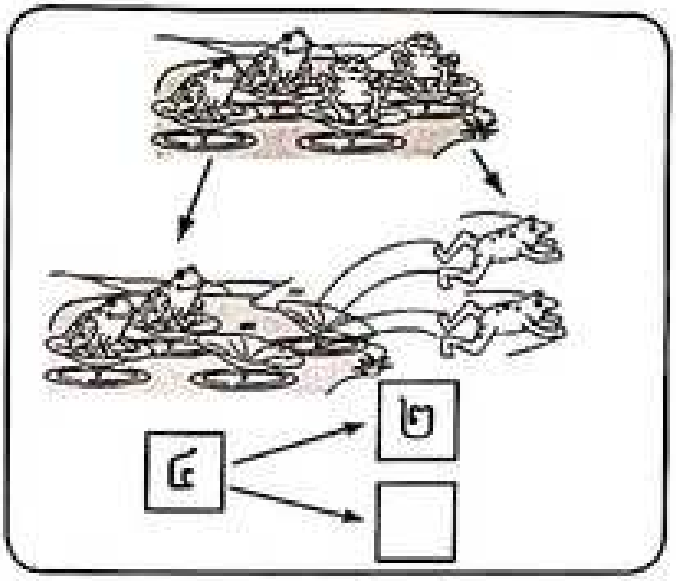

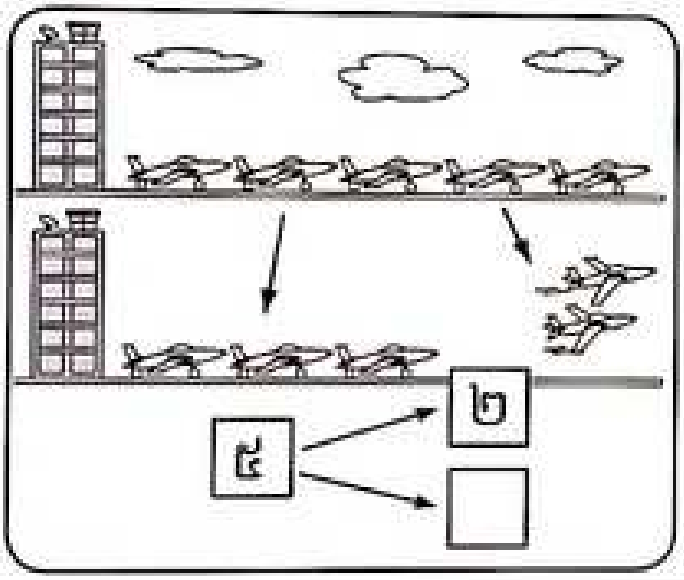

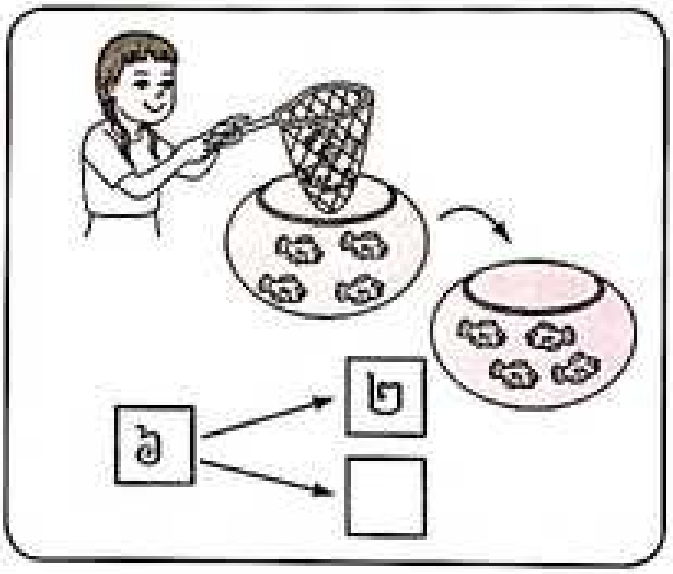

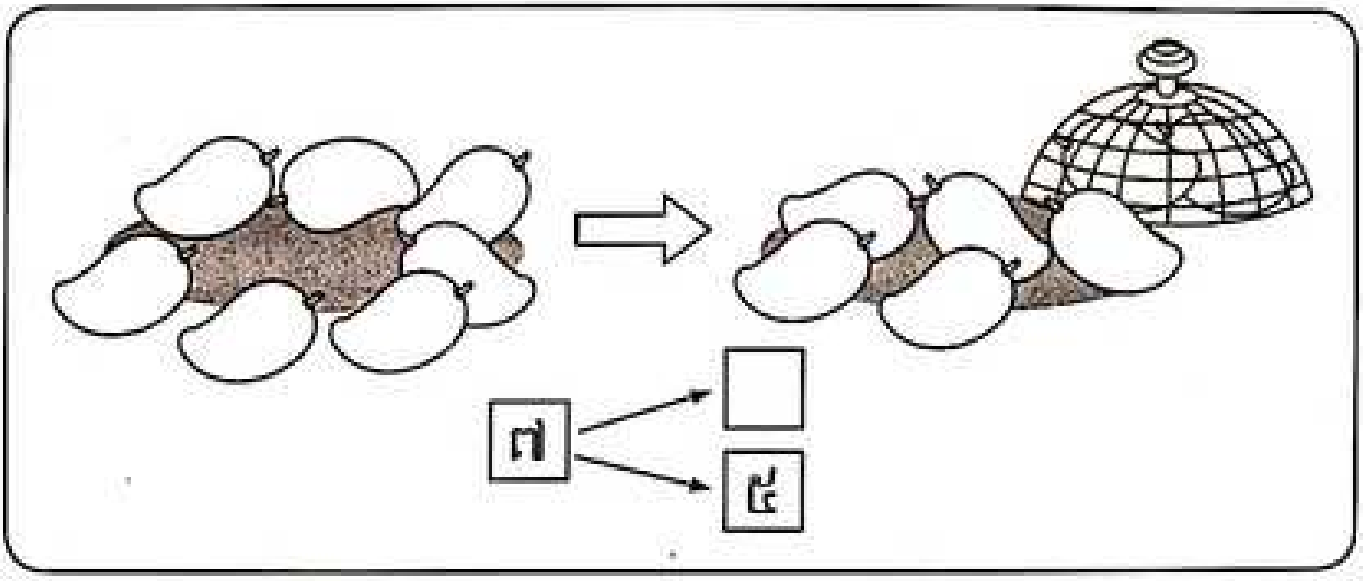

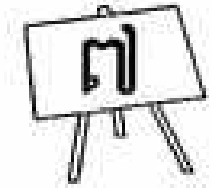

ចូរបំពេញចំនួនក្នុង ☐ ខាងក្រោម

វិធីបូក វិធីដកចំនួន ដែលមានលេខ ១ខ្ទង់

វិធីបូកត្រឹម ៥

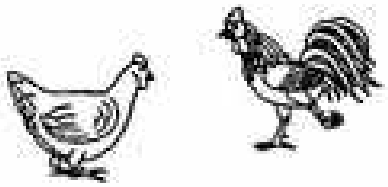

$$\begin{array}{r} ១ \\ + \; ១ \\ \hline ២ \end{array}$$

១ + ១ = ២

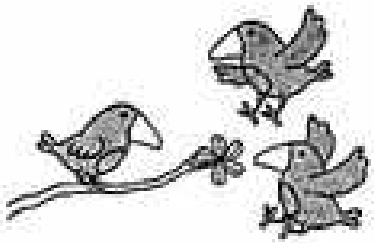

$$\begin{array}{r} ១ \\ + \; ២ \\ \hline ៣ \end{array}$$

១ + ២ = ៣

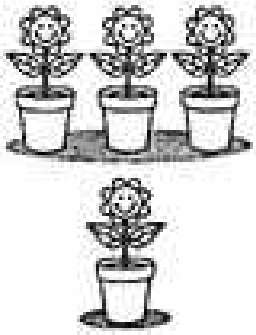

$$\begin{array}{r} ៣ \\ + \; ១ \\ \hline ៤ \end{array}$$

៣ + ១ = ៤

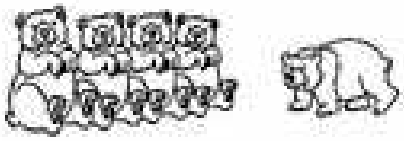

$$\begin{array}{r} ៤ \\ + \; ១ \\ \hline ៥ \end{array}$$

៤ + ១ = ៥

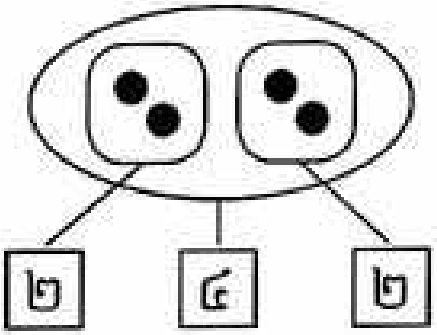

២ + ២ = ៤

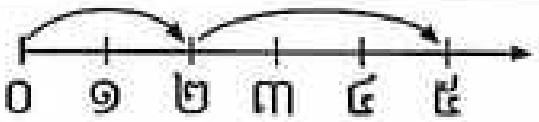

២ + ៣ = ៥

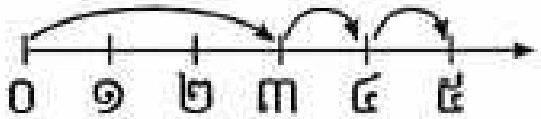

៣ + ១ + ១ = ៥

១. ចូរបំពេញចំនួនក្នុង □

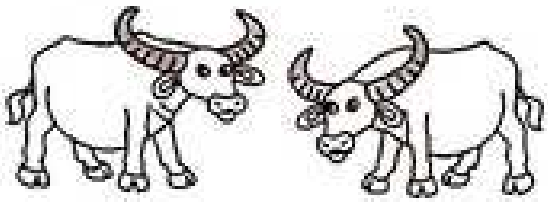

១ + ១ = ២

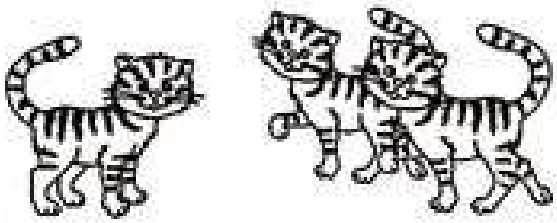

១ + ២ = □

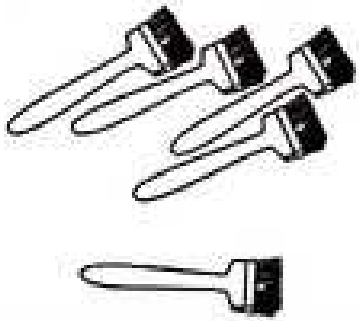

□ + ១ = ៥

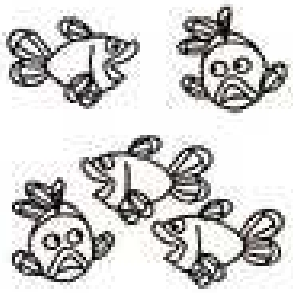

២ + □ = □

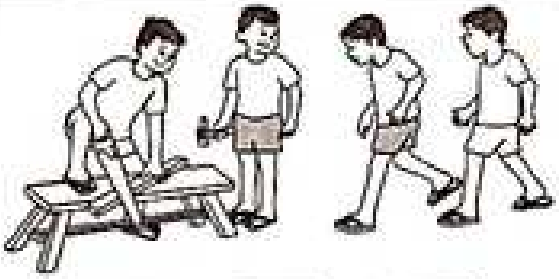

□ + □ = □

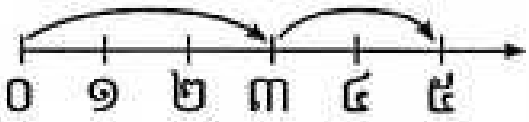

□ + □ = □

២. ចូរបំពេញចំនួន

១ + ២ = ...	១ + ៤ = ...			
២ + ១ = ...	៤ + ១ = ...	៣ + ១ = ...	៤ + ១ = ...	៣ + ២ = ...
១ + ៣ = ...	២ + ៣ = ...			
៣ + ១ = ...	៣ + ២ = ...			

វិធីបូកនឹង ០

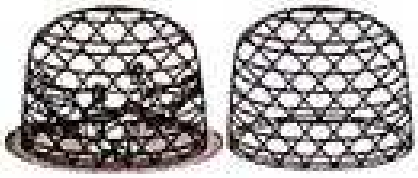

$$\begin{array}{r} ៣ \\ +\ ០ \\ \hline ៣ \end{array}$$

៣ + ០ = ៣

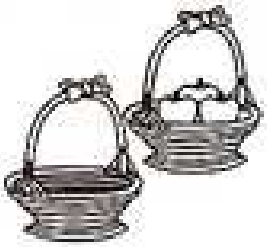

$$\begin{array}{r} ០ \\ +\ ៣ \\ \hline ៣ \end{array}$$

០ + ៣ = ៣

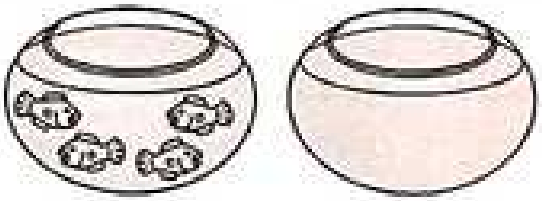

៤ + ០ = ៤

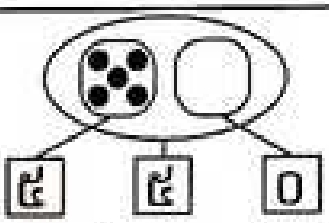

៥ + ០ = ៥ ០ + ៥ = ៥

៥ + ០ = ០ + ៥

លំហាត់

១. ចូរបំពេញចំនួនក្នុង □

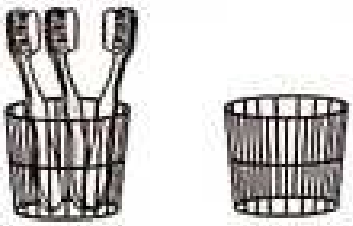

□ + ០ = □

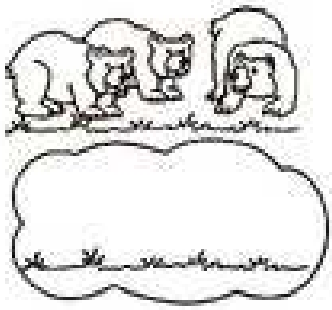

$$\begin{array}{r} ៣ \\ +\ \square \\ \hline \square \end{array}$$

២. ចូរបំពេញចំនួន

១ + ០ = ...	៣ + ០ = ...	០ + ៥ = ៥ + ...
០ + ១ = ...	០ + ៣ = ...	៤ + ០ = ០ + ...
២ + ០ = ...	៤ + ០ = ...	២ + ០ = ០ + ...
០ + ២ = ...	០ + ៤ = ...	០ + ១ = ១ + ...

លំហាត់សាឡើងវិញ

១. ចូរបំពេញចំនួនក្នុង □

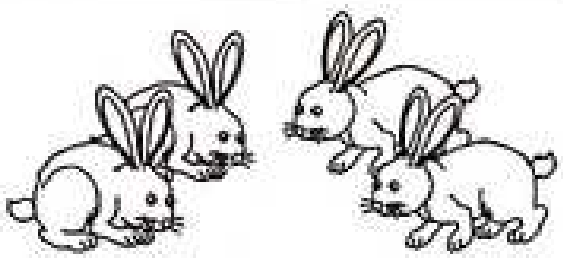

□ ២ + □ = □

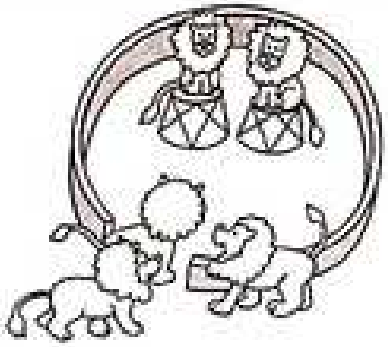

+ □
  ៣
  □

២. ចូរបំពេញចំនួន

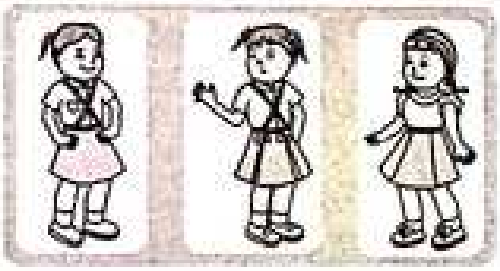

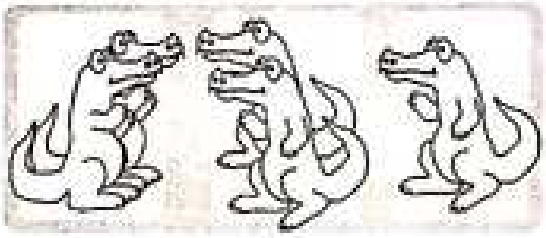

១ + ១ + ១ = ៣

១ + ១ + ០ = ...

១ + ១ + ៣ = ...

២ + ២ + ១ = ...

២ + ៣ + ០ = ...

៣ + ១ + ១ = ...

៣. ចូរបំពេញចំនួន

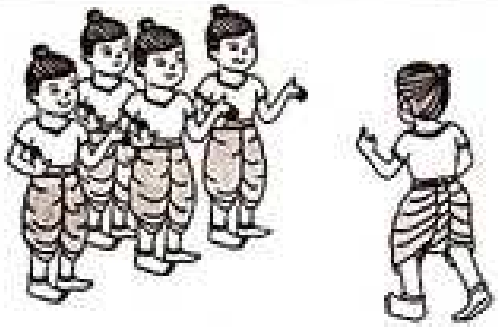

+	១	២
១	២	៣
២	៣	៤

+	១	២	៣
១			
២			

□ + □ = □

វិធីដកដែលភ្ជាប់នឹងមួយត្រឹម ៥

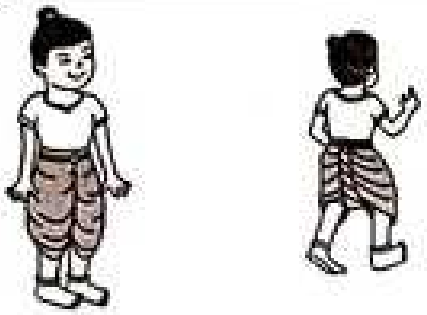

$$\begin{array}{r} ២ \\ -\ ១ \\ \hline ១ \end{array}$$

២ - ១ = ១

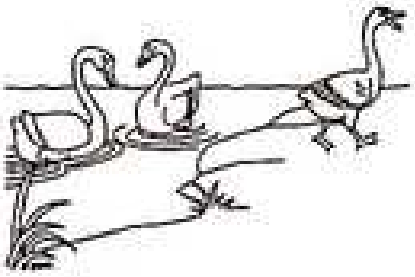

$$\begin{array}{r} ៣ \\ -\ ១ \\ \hline ២ \end{array}$$

៣ - ១ = ២

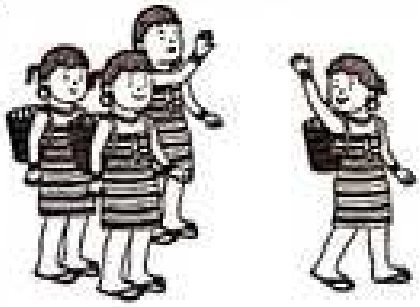

$$\begin{array}{r} ៤ \\ -\ ១ \\ \hline ៣ \end{array}$$

៤ - ១ = ៣

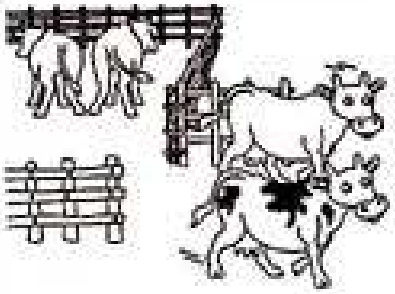

$$\begin{array}{r} ៤ \\ -\ ២ \\ \hline ២ \end{array}$$

៤ - ២ = ២

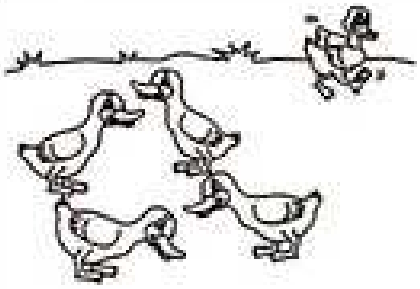

$$\begin{array}{r} ៥ \\ -\ ១ \\ \hline ៤ \end{array}$$

៥ - ១ = ៤

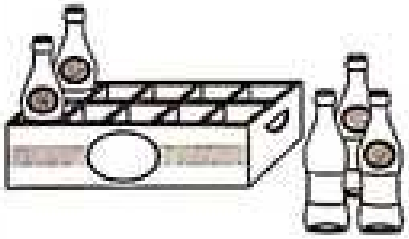

$$\begin{array}{r} ៥ \\ -\ ៣ \\ \hline ២ \end{array}$$

៥ - ៣ = ២

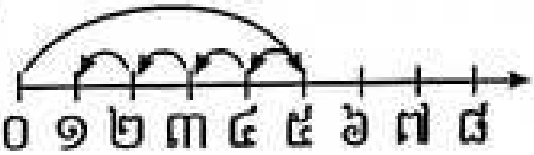

៥ - ៤ = ១

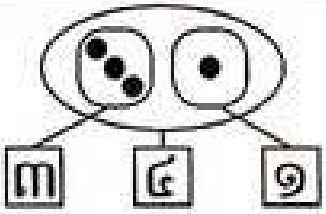

៣ + ១ = ៤ ៤ - ១ = ៣

១ + ៣ = ៤ ៤ - ៣ = ១

លំហាត់

១. ចូរបំពេញចំនួនក្នុង □

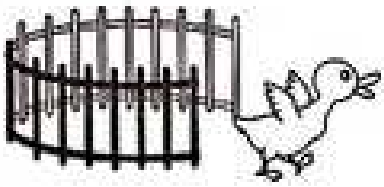

$$\begin{array}{r} ១ \\ - \quad ១ \\ \hline ០ \end{array}$$

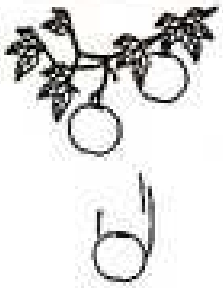

$$\begin{array}{r} \square \\ - \quad ១ \\ \hline \square \end{array}$$

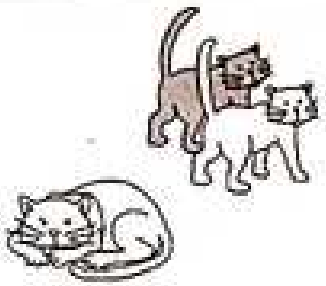

$$\begin{array}{r} ៣ \\ - \quad \square \\ \hline \square \end{array}$$

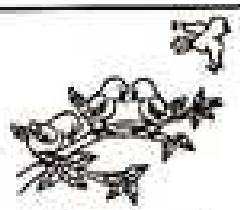

$$៤ - \square = \square$$

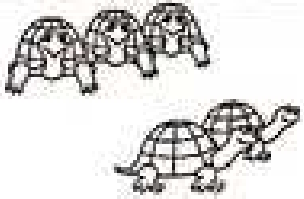

$$\square - ២ = \square$$

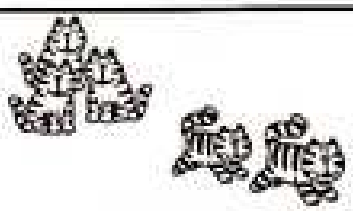

$$៥ - \square = \square$$

២. ចូរបំពេញចំនួន

១	២	២	៣	៥	៥
- ១	- ១	- ២	- ១	- ២	- ៣
...	...	...	...	...	...

៣. ចូរបំពេញសញ្ញា > < និង =

៤ - ២ < ៣	៥ - ៣ ... ២	៥ - ២ ... ៣
៣ > ៥ - ៣	២ ... ៥ - ៤	០ ... ៥ - ៤

វិធីដកនឹង ០

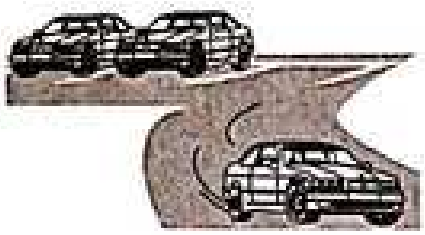

$$\begin{array}{r} ៣ \\ -\ ១ \\ \hline ២ \end{array}$$

៣ - ១ = ២

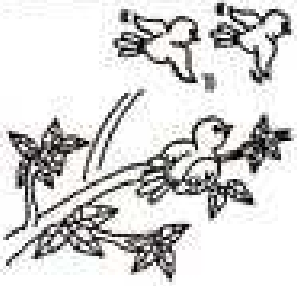

$$\begin{array}{r} ៣ \\ -\ ២ \\ \hline ១ \end{array}$$

៣ - ២ = ១

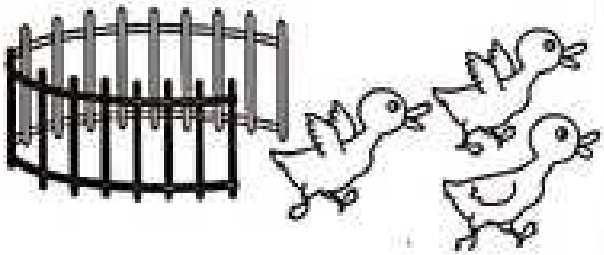

៣ - ៣ = ០

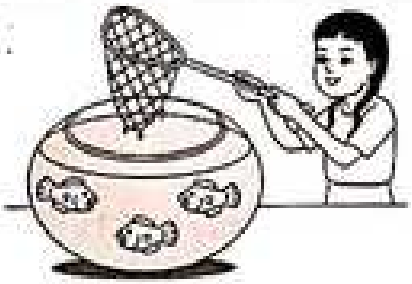

៣ - ០ = ៣

លំហាត់

១. ចូរបំពេញចំនួនក្នុង □

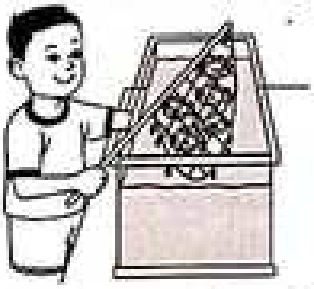

៥ - ៥ = □

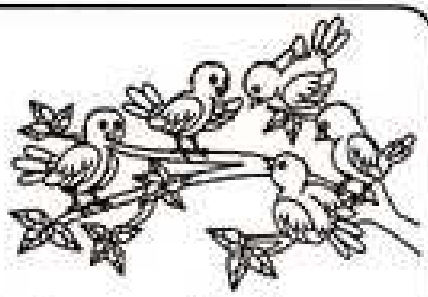

□ - ០ = □

២. ចូរបំពេញចំនួន

១ - ០ = ...	៥ - ០ = ...	៤ - ៤ = ...
៣ - ០ = ...	២ - ២ = ...	៣ - ២ - ១ = ...

លំហាត់សាឡើងវិញ

១. ចូរបំពេញចំនួនក្នុង □

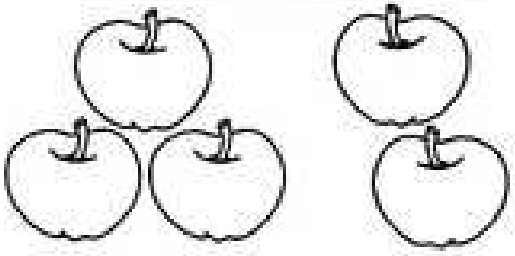

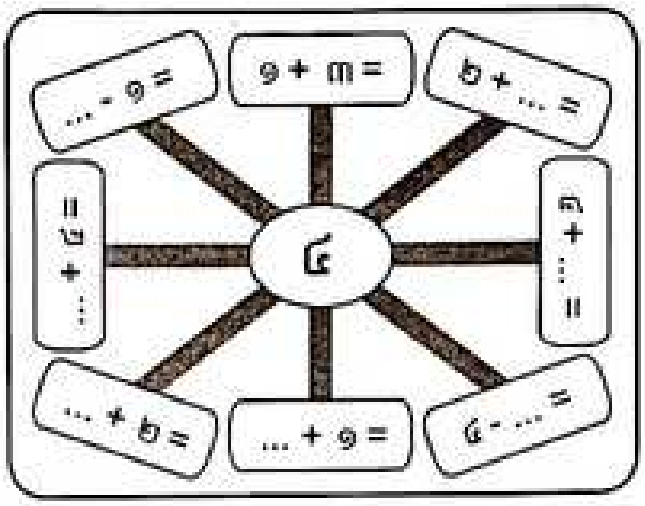

៣ + ២ = □ ៥ - ២ = □

២ + ៣ = □ ៥ - ៣ = □

២. ចូរភាប់បន្ថែមនិងបន្ថយចំនួនរួចបំពេញក្នុង □

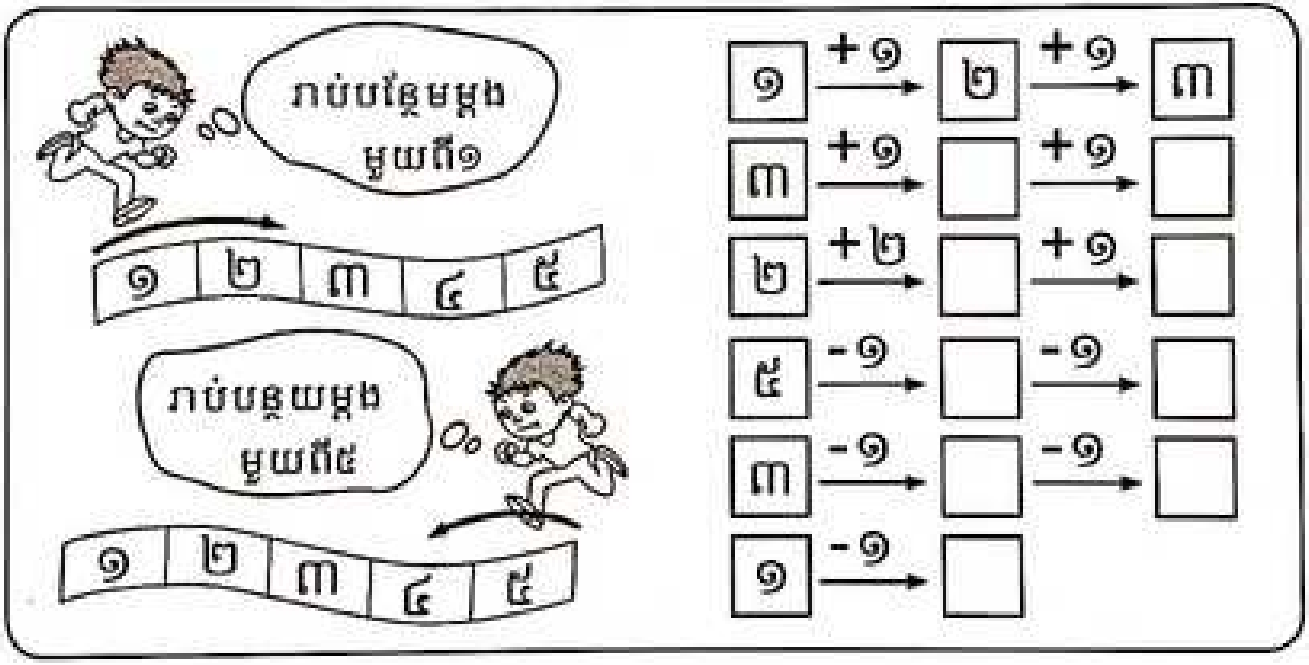

៣. តើនៅសល់ចាំងចាំងប៉ុន្មាន?

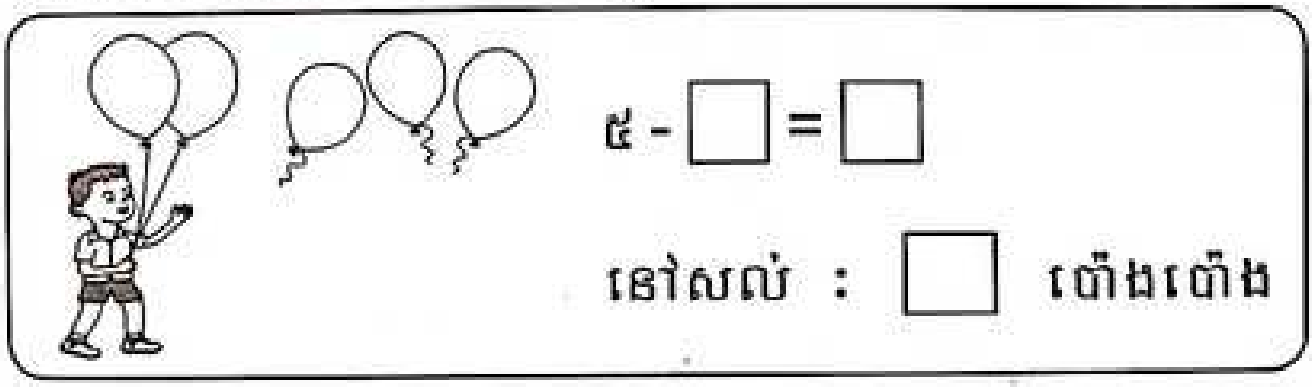

វិធីបូកត្រឹម ៦

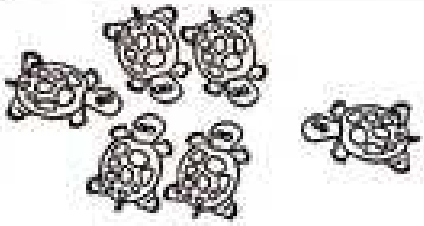

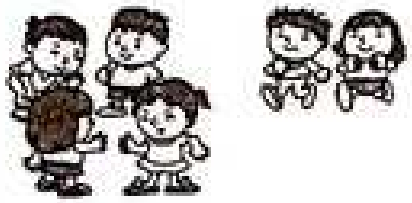

$$\begin{array}{r} ៥ \\ + \; ១ \\ \hline ៦ \end{array}$$

៥ + ១ = ៦

$$\begin{array}{r} ៤ \\ + \; ២ \\ \hline ៦ \end{array}$$

៤ + ២ = ៦

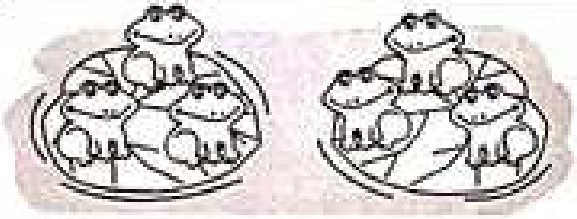

៣ + ៣ = ៦

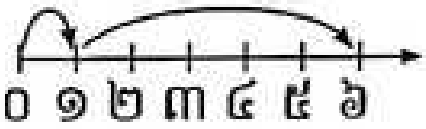

១ + ៥ = ៦

លំហាត់

ចូរបំពេញចំនួនក្នុង □

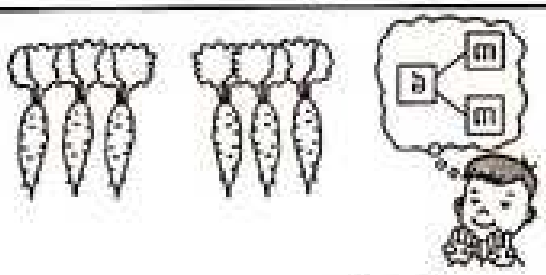

៣ + ៣ = □

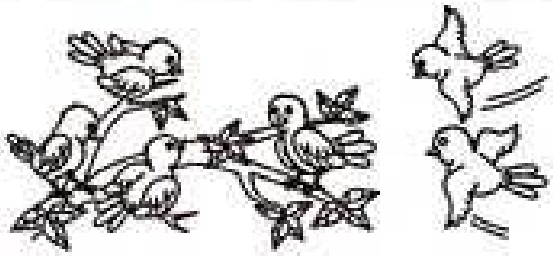

៤ + □ = □

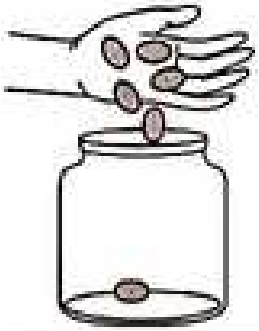

$$\begin{array}{r} \square \\ + \; \square \\ \hline \square \end{array}$$

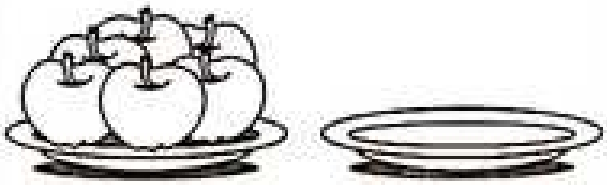

□ + ០ = □

វិធីដកដែលតួទីមួយត្រឹម ៦

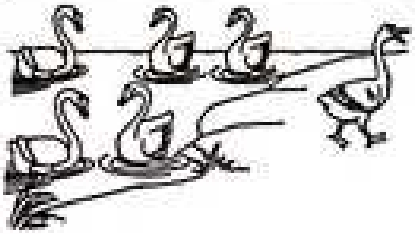

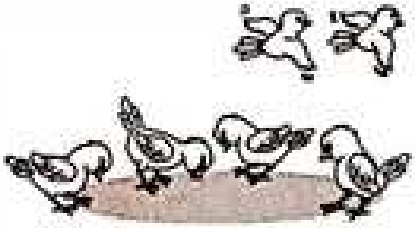

$$\begin{array}{r} ៦ \\ -\ ១ \\ \hline ៥ \end{array}$$

៦ - ១ = ៥

$$\begin{array}{r} ៦ \\ -\ ២ \\ \hline ៤ \end{array}$$

៦ - ២ = ៤

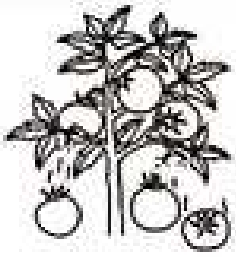

៦ - ៣ = ៣

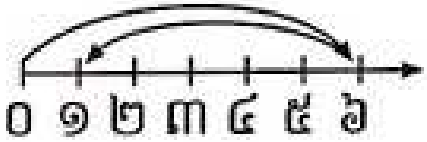

៦ - ៥ = ១

លំហាត់

ចូរបំពេញចំនួនក្នុង □

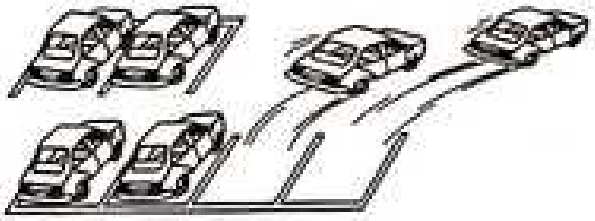

៦ - ២ = □

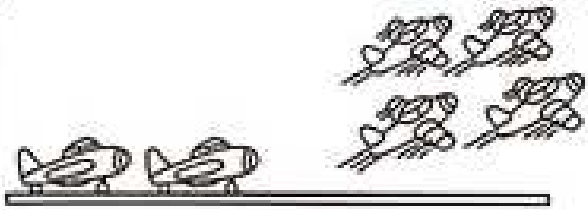

□ - ៤ = □

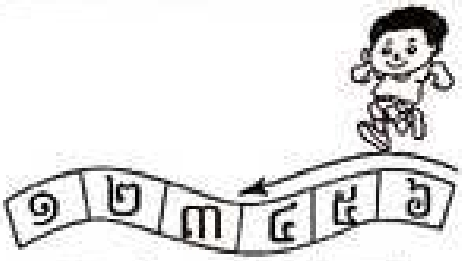

□ - ៣ = □

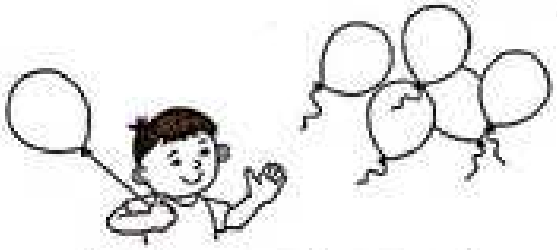

□ - □ = □

វិធីបូកត្រឹម ៧

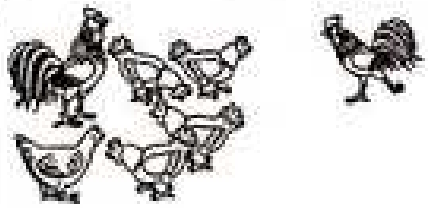

$$\begin{array}{r} ៦ \\ +\ ១ \\ \hline ៧ \end{array}$$

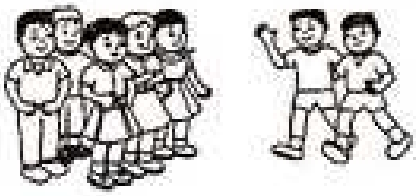

៦ + ១ = ៧

$$\begin{array}{r} ៥ \\ +\ ២ \\ \hline ៧ \end{array}$$

៥ + ២ = ៧

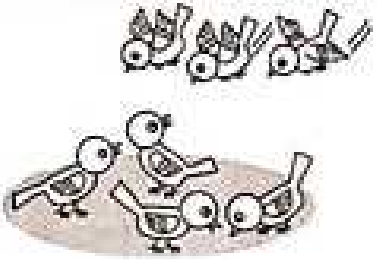

៤ + ៣ = ៧

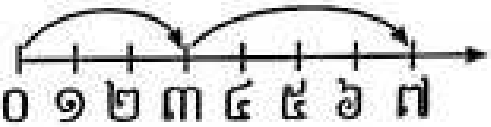

៣ + ៤ = ៧

៣ + ៤ = ៤ + ៣

លំហាត់

ចូរបំពេញចំនួនក្នុង □

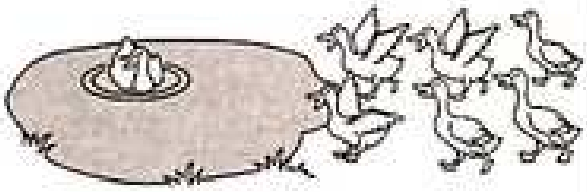

១ + □ = □

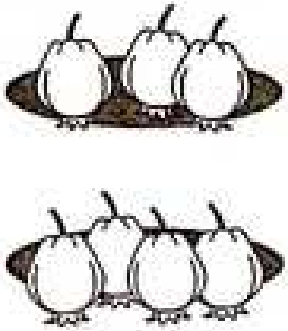

$$\begin{array}{r} ៣ \\ +\ \square \\ \hline \square \end{array}$$

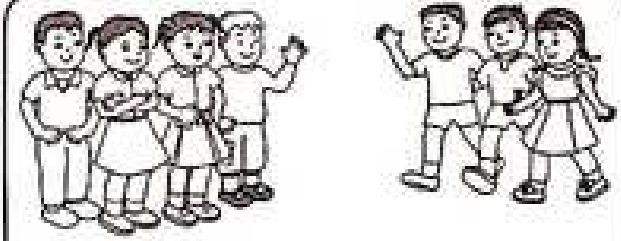

□ + □ = □

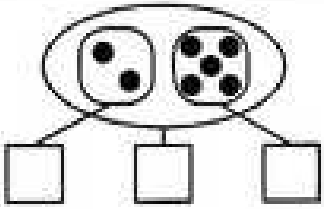

២ + □ = ៥ + □

វិធីដកដែលតួលេខមួយត្រឹម ៧

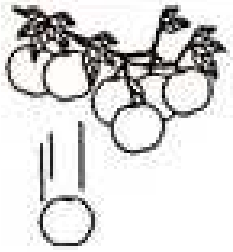

$$\begin{array}{r} ៧ \\ -\ ១ \\ \hline ៦ \end{array}$$

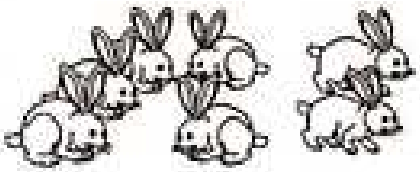

៧ - ១ = ៦

$$\begin{array}{r} ៧ \\ -\ ២ \\ \hline ៥ \end{array}$$

៧ - ២ = ៥

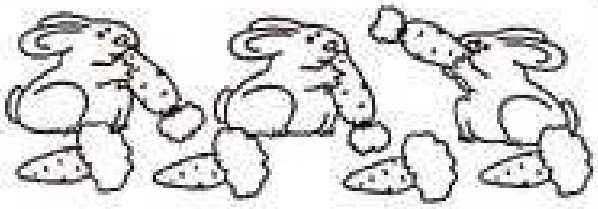

៧ - ៣ = ៤

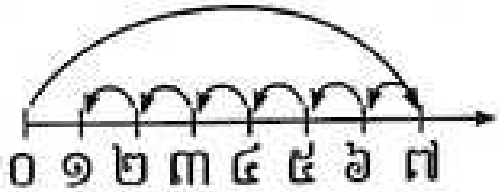

៧ - ៦ = ១

លំហាត់

ចូរបំពេញចំនួនក្នុង □

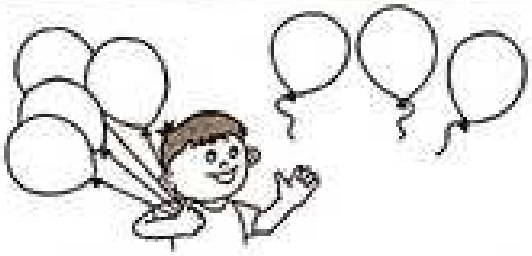

□ - ☐ ៣ ☐ = ៤

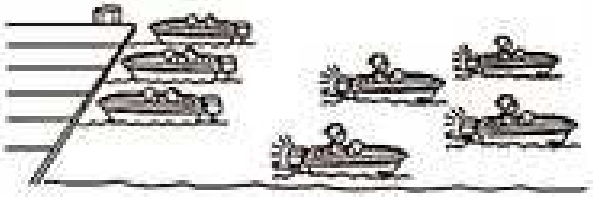

៧ - □ = □

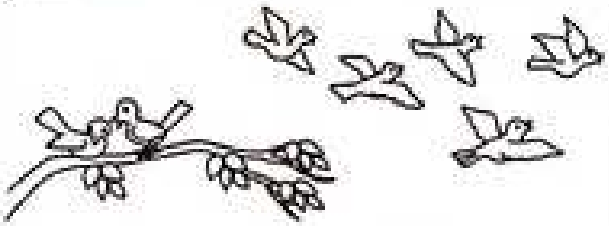

□ - □ = □

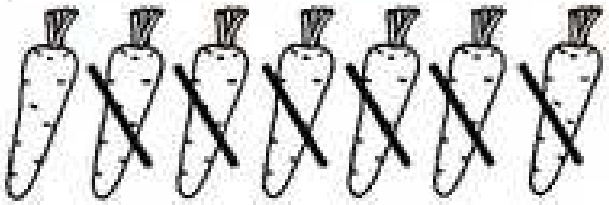

□ - □ = □

វិធីបូកត្រឹម ៨

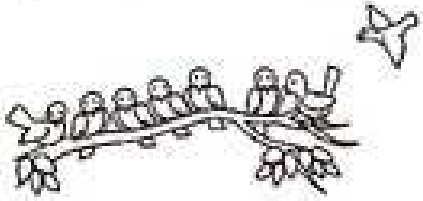

$$\begin{array}{r} ៧ \\ +\ ១ \\ \hline ៨ \end{array}$$

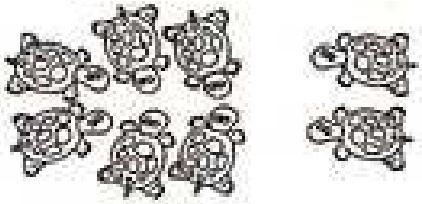

៧ + ១ = ៨

$$\begin{array}{r} ៦ \\ +\ ២ \\ \hline ៨ \end{array}$$

៦ + ២ = ៨

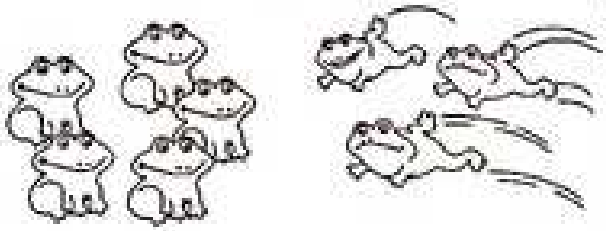

៥ + ៣ = ៨

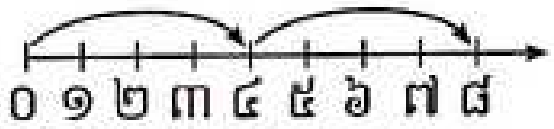

៤ + ៤ = ៨

លំហាត់

ចូរបំពេញចំនួនក្នុង □

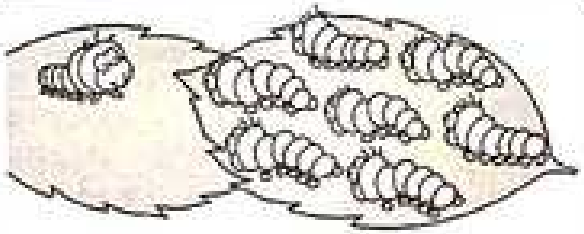

១ + □ = □

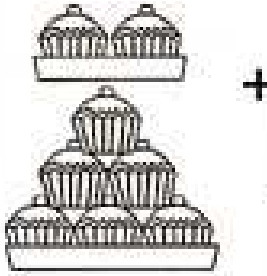

$$\begin{array}{r} ២ \\ +\ \square \\ \hline \square \end{array}$$

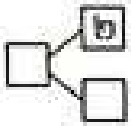

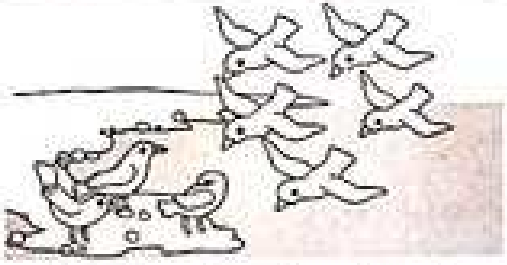

□ + □ = □

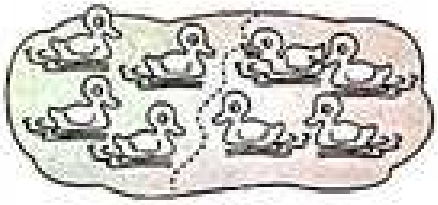

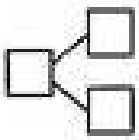

□ + □ = □

១ វិធីដកដែលក្នុងមួយត្រឹម ៨

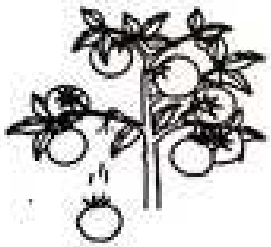

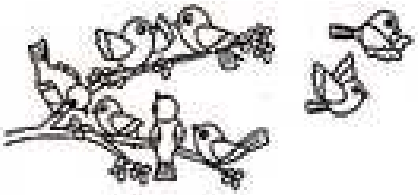

$$\begin{array}{r} ៨ \\ -\ ១ \\ \hline ៧ \end{array}$$

៨ - ១ = ៧

$$\begin{array}{r} ៨ \\ -\ ២ \\ \hline ៦ \end{array}$$

៨ - ២ = ៦

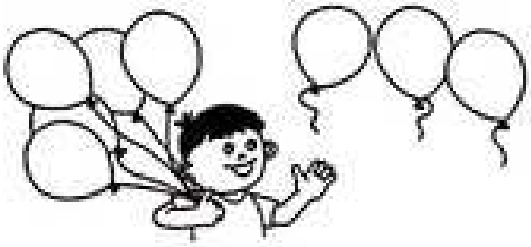

៨ - ៣ = ៥

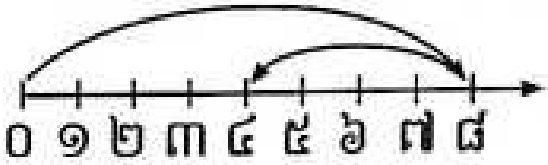

៨ - ៤ = ៤

លំហាត់

ចូរបំពេញចំនួនក្នុង □

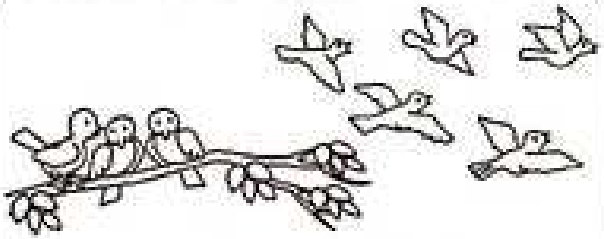

៨ - □ = □

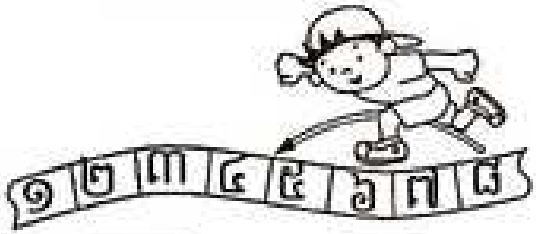

□ - ៤ = □

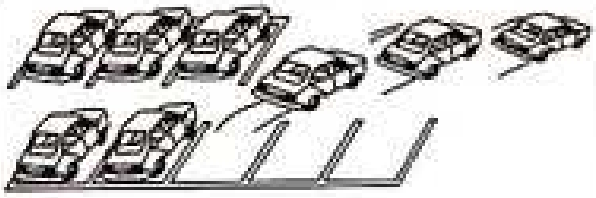

□ - □ = □

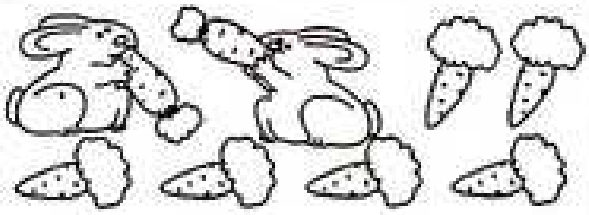

□ - □ = □

វិធីបូកត្រឹម ៩

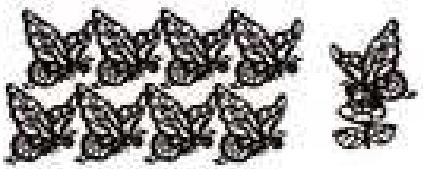

$$\begin{array}{r} ៨ \\ + \quad ១ \\ \hline ៩ \end{array}$$

៨ + ១ = ៩

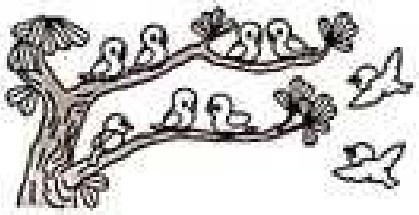

$$\begin{array}{r} ៧ \\ + \quad ២ \\ \hline ៩ \end{array}$$

៧ + ២ = ៩

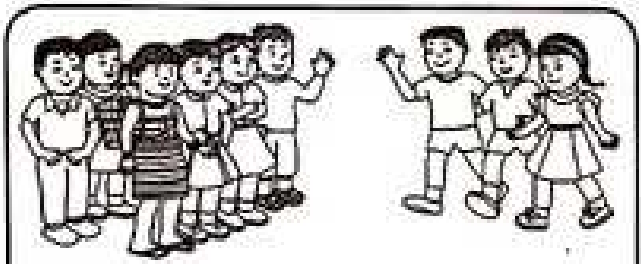

៦ + ៣ = ៩

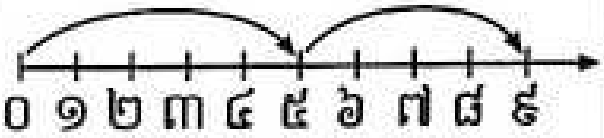

៥ + ៤ = ៩

លំហាត់

ចូរបំពេញចំនួនក្នុង □

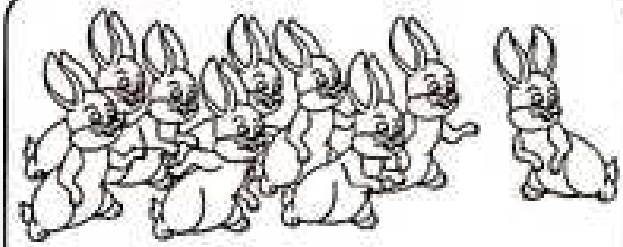

៨ + ១ = □

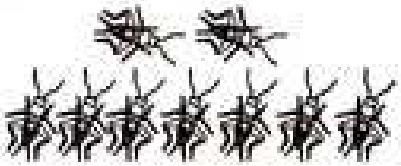

$$\begin{array}{r} ២ \\ + \quad \square \\ \hline \square \end{array}$$

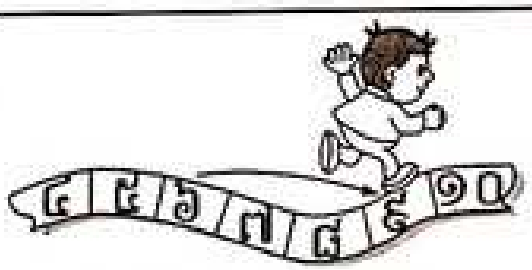

□ + ៣ = □

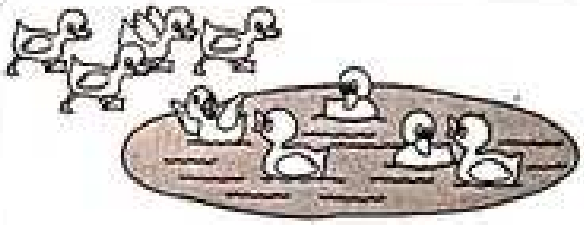

□ + □ = □

វិធីដកដែលតួទីមួយក្រឹម ៩

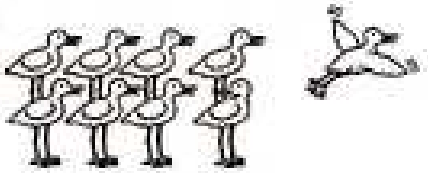

$$\begin{array}{r} ៩ \\ -\ ១ \\ \hline ៨ \end{array}$$

៩ - ១ = ៨

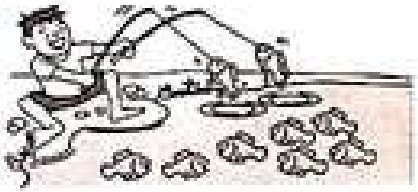

$$\begin{array}{r} ៩ \\ -\ ២ \\ \hline ៧ \end{array}$$

៩ - ២ = ៧

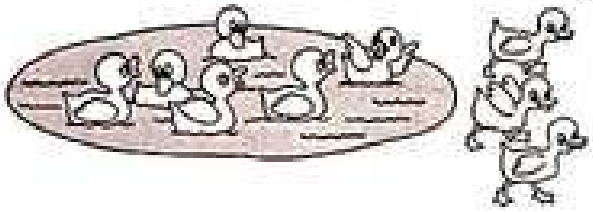

៩ - ៣ = ៦

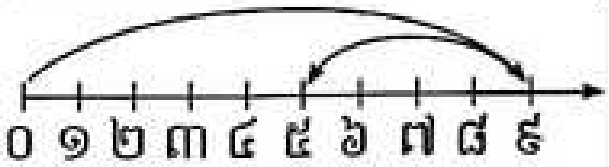

៩ - ៤ = ៥

លំហាត់

ចូរបំពេញចំនួនក្នុង □

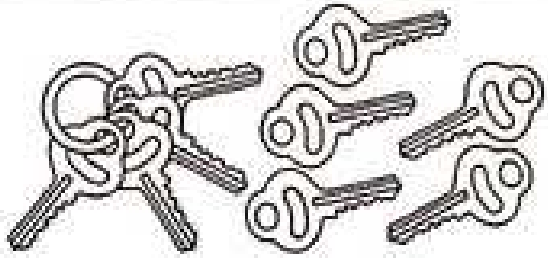

៩ - ៥ = □

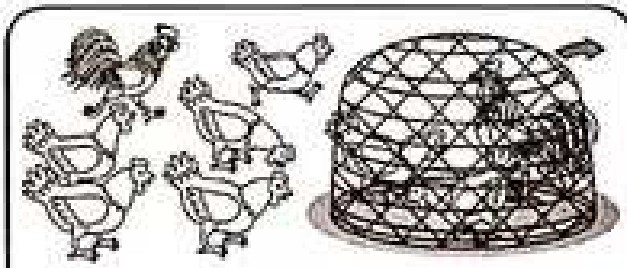

៩ - □ = □

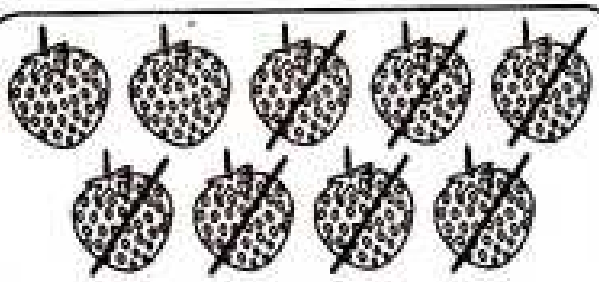

□ - □ = ២

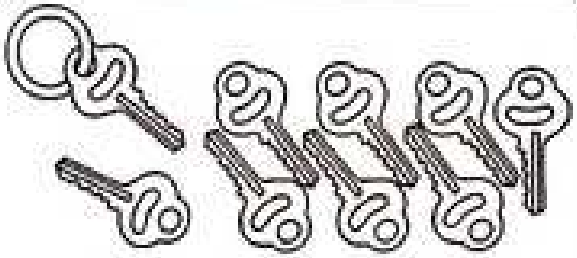

□ - □ = □

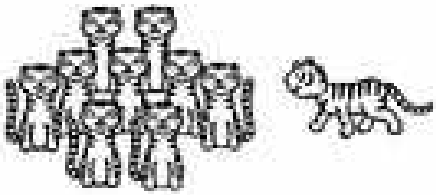

$$\begin{array}{r} ៩ \\ + \; ១ \\ \hline ១០ \end{array}$$

៩ + ១ = ១០

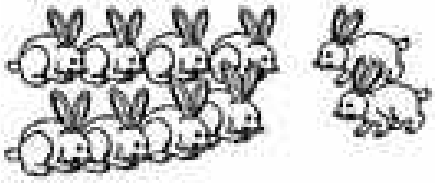

$$\begin{array}{r} ៨ \\ + \; ២ \\ \hline ១០ \end{array}$$

៨ + ២ = ១០

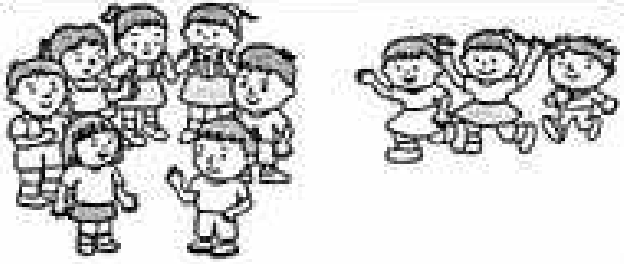

៧ + ៣ = ១០

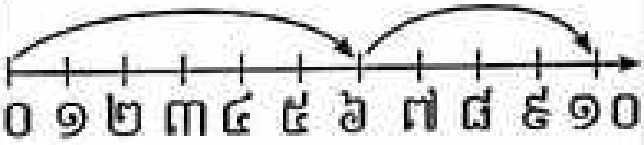

៦ + ៤ = ១០

លំហាត់

ចូរបំពេញចំនួនក្នុង □

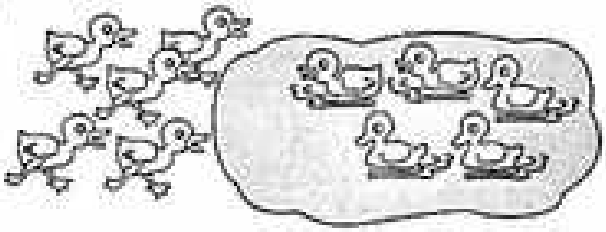

៥ + □ = ១០

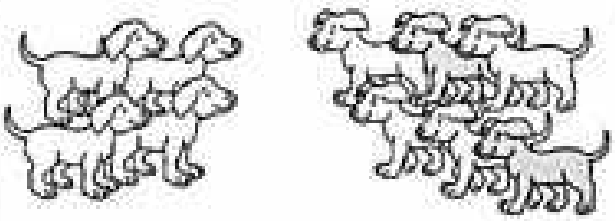

□ + ៤ = ១០

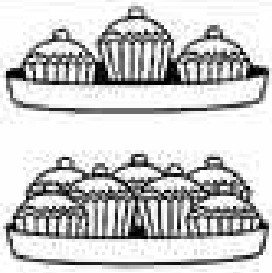

១០ = □ + □

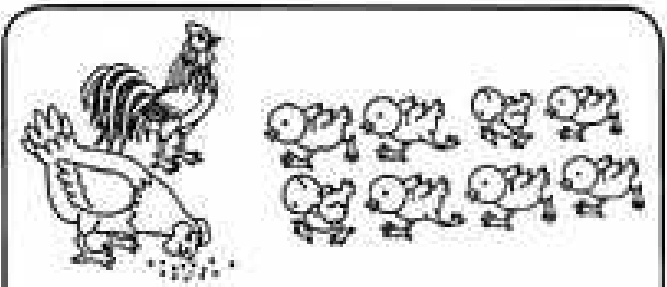

□ + □ = ១០

វិធីដកដែលតួនីមួយត្រឹម ១០

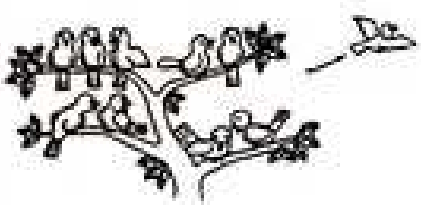

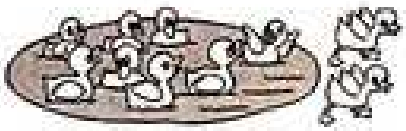

$$\begin{array}{r} ១០ \\ -\ ១ \\ \hline ៩ \end{array}$$

១០ - ១ = ៩

$$\begin{array}{r} ១០ \\ -\ ២ \\ \hline ៨ \end{array}$$

១០ - ២ = ៨

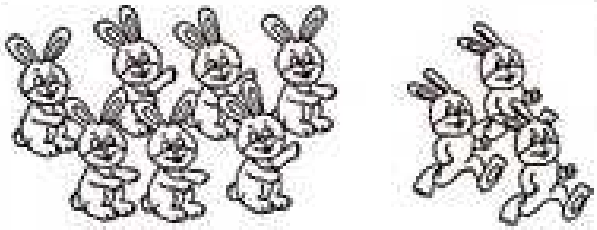

១០ - ៣ = ៧

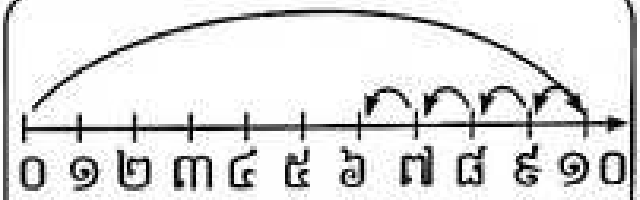

១០ - ៤ = ៦

លំហាត់

ចូរបំពេញចំនួនក្នុង □

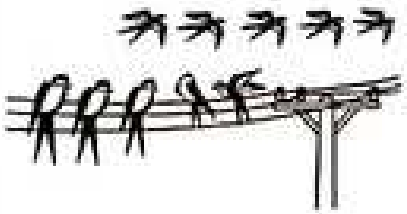

$$\begin{array}{r} ១០ \\ -\ ៥ \\ \hline \square \end{array}$$

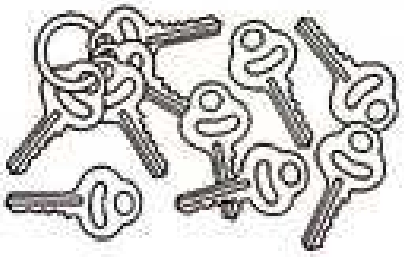

$$\begin{array}{r} \square \\ -\ ៦ \\ \hline \square \end{array}$$

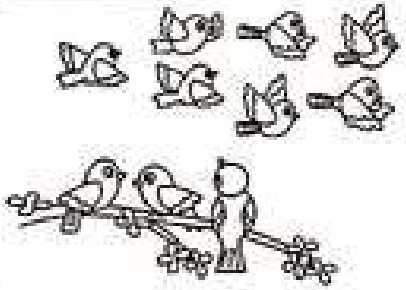

$$\begin{array}{r} ១០ \\ -\ \square \\ \hline \square \end{array}$$

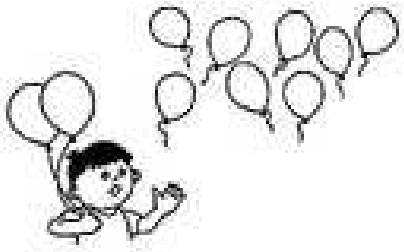

$$\begin{array}{r} ១០ \\ -\ \square \\ \hline \square \end{array}$$

លំហាត់សាឡើងវិញ

ចូរបំពេញចំនួន

១ + ៩ = ...		១០ - ១ = ...
២ + ៨ = ...		១០ - ២ = ...
៣ + ៧ = ...		១០ - ៣ = ...
៤ + ៦ = ...		១០ - ៤ = ...
៥ + ៥ = ...		១០ - ៥ = ...

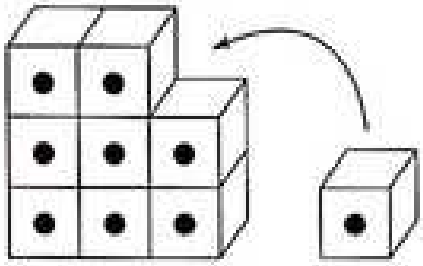

៨ + ☐ = ☐

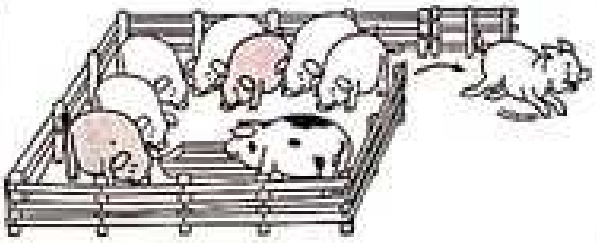

៩ - ☐ = ☐

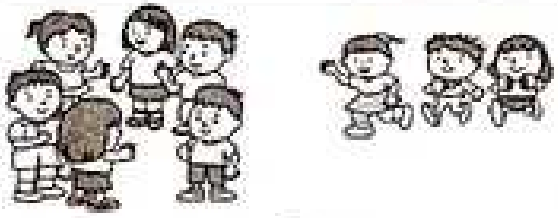

ក្មេងទាំងអស់មានចំនួន...

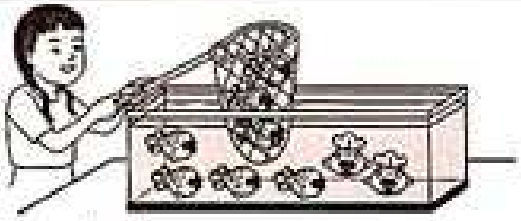

៦ + ☐ = ☐

នៅសល់ត្រី ...

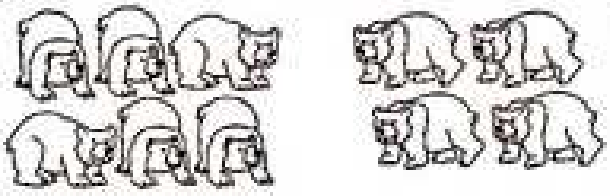

☐ - ☐ = ☐

ខ្វាឃ្មុំទាំងអស់មានចំនួន...

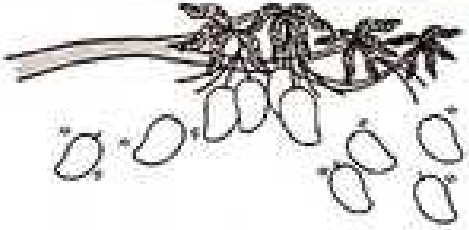

☐ + ☐ = ☐

នៅសល់ផ្លែស្វាយចំនួន ...

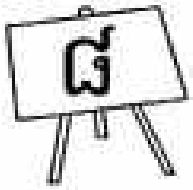

☐ - ☐ = ☐

ចំណែក

ចំណែកស្មើគ្នា

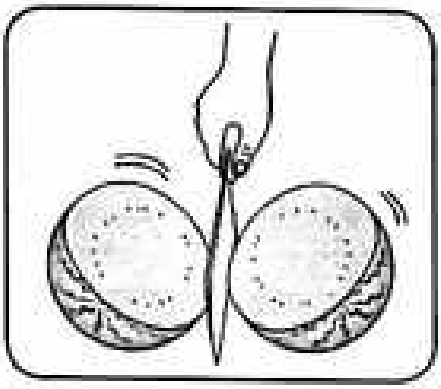

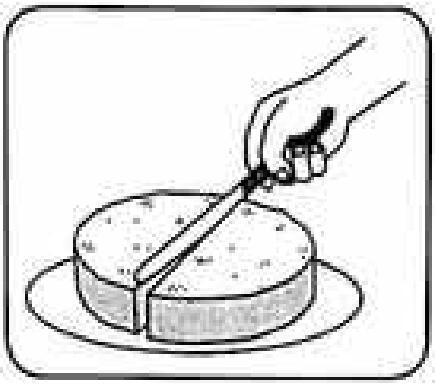

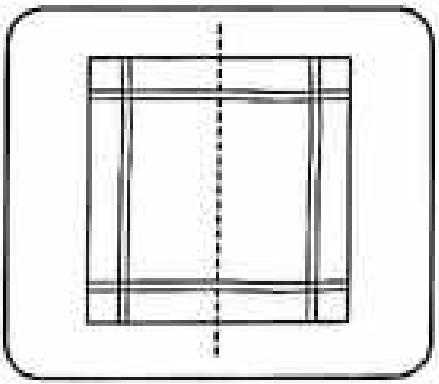

ចំណែកមិនស្មើគ្នា

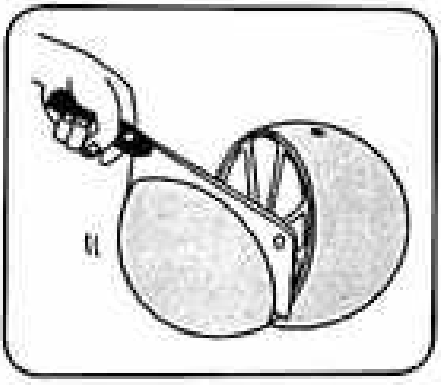

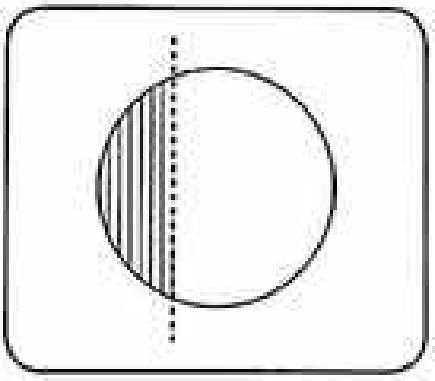

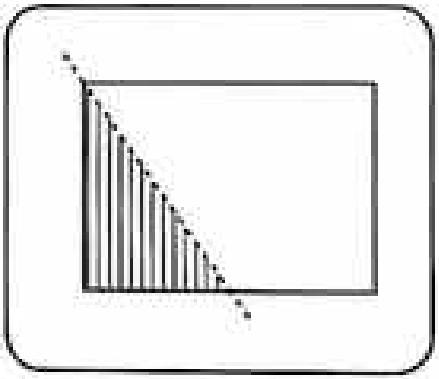

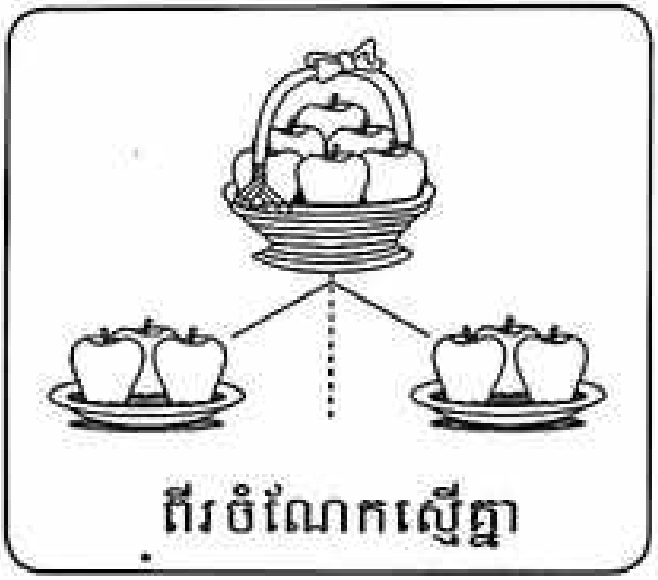

ពីរចំណែកស្មើគ្នា

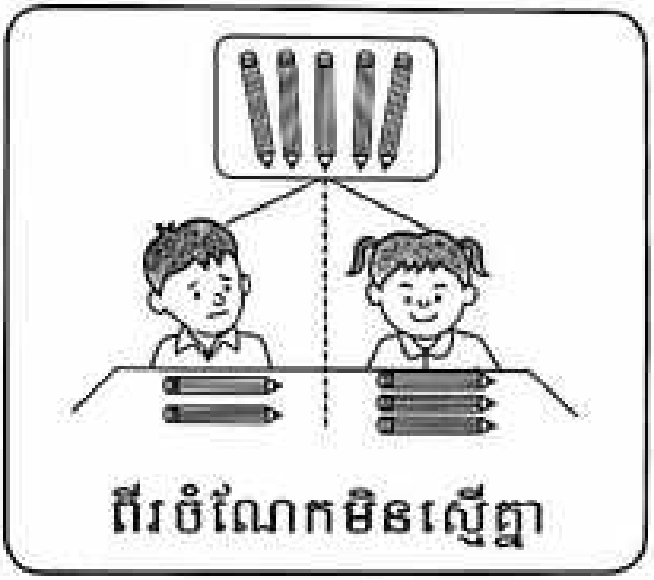

ពីរចំណែកមិនស្មើគ្នា

លំហាត់

១. ចូរវង់រូបដែលបង្ហាញចំណែកស្មើគ្នា

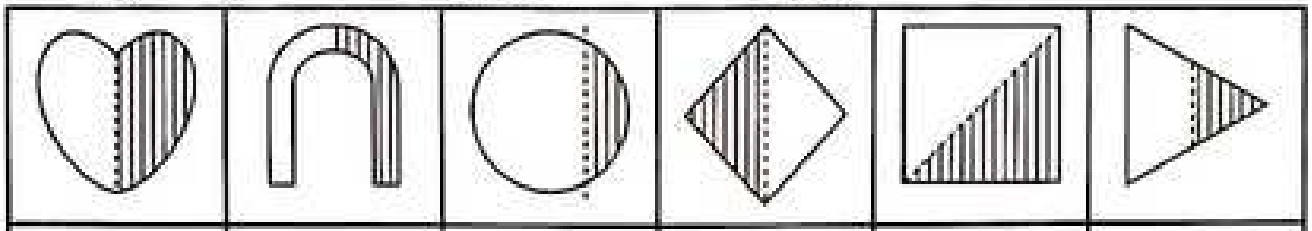

ក	ខ	គ	ឃ	ង	ច

២. ចូរវង់រូបដែលបង្ហាញចំណែកមិនស្មើគ្នា

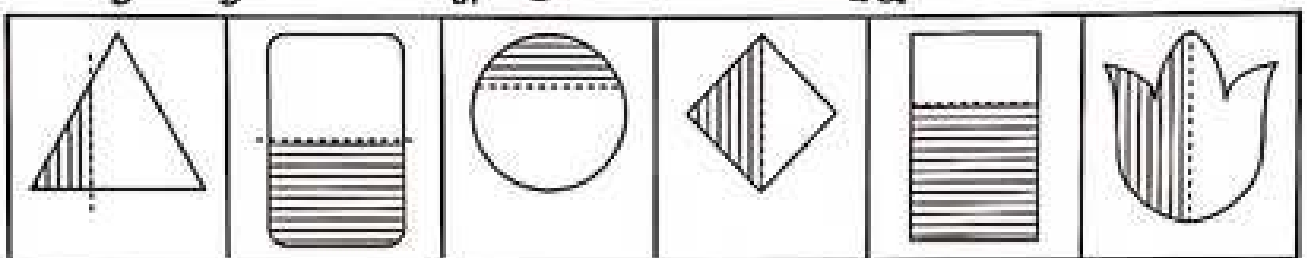

ក	ខ	គ	ឃ	ង	ច

៣. ចូរបំពេញក្នុង ☐

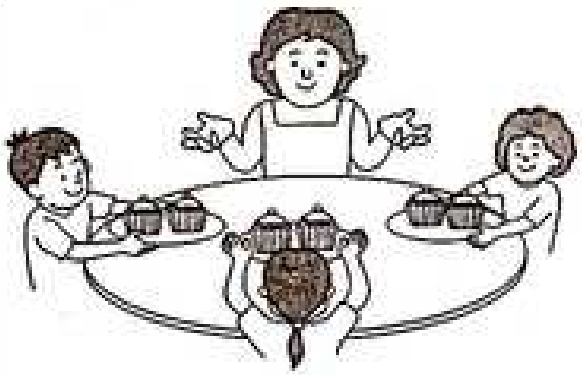

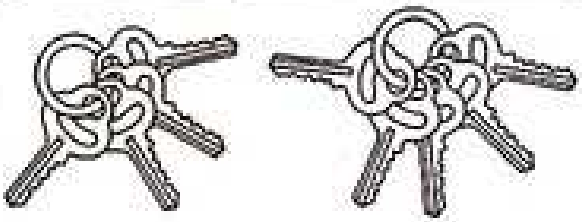

នំទាំងអស់មាន ☐

ចែកជា ☐ ចំណែកស្មើគ្នា

ហើយកូនម្នាក់ៗ ចាននំ ☐

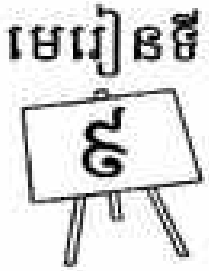

ចូរគូស ✓ ក្នុង ☐ ដែលត្រូវ :

ក្រុមទាំងពីរមានសោ

- ស្មើគ្នា ☐
- មិនស្មើគ្នា ☐

ផរណីមាត្រ

ចំណុចនិងបន្ទាត់

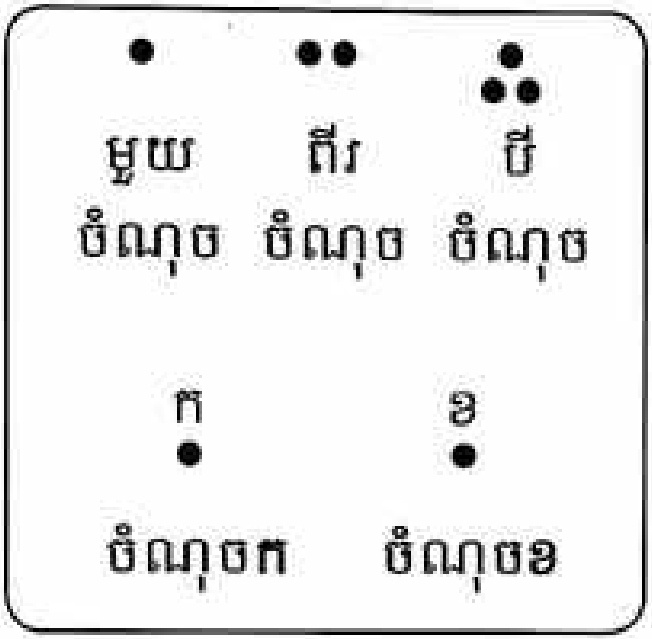

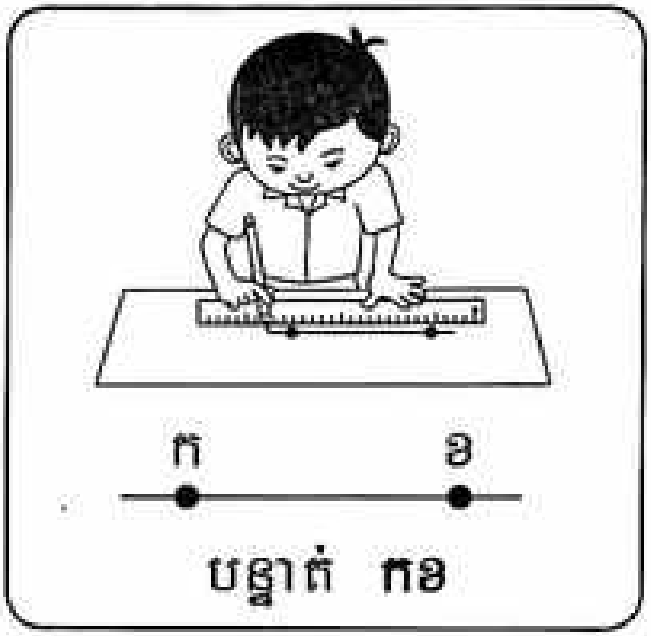

ខ្សែកាត់និងខ្សែកោង

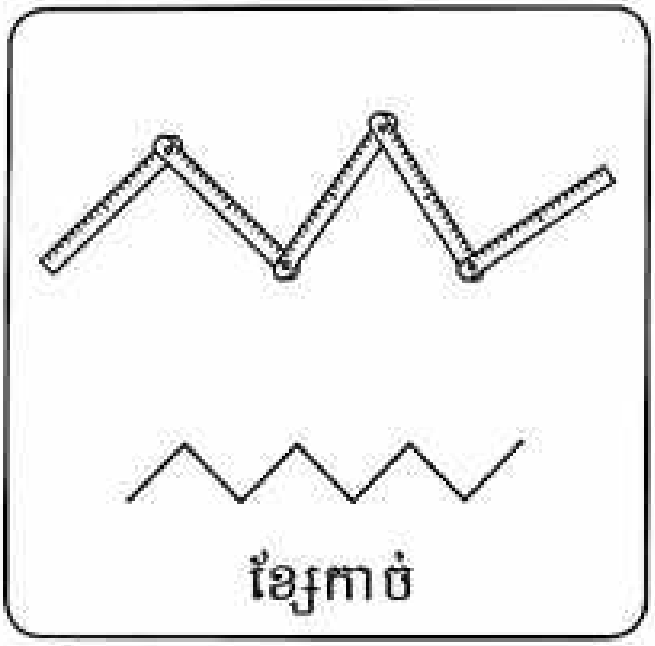

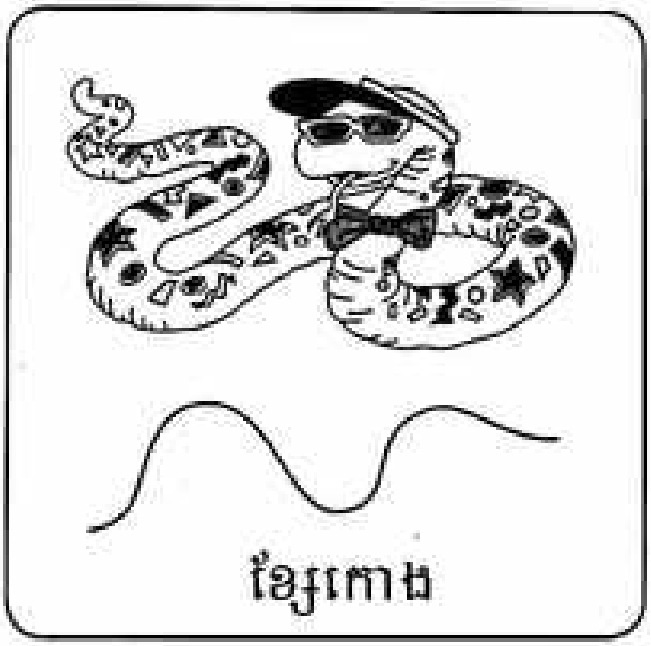

លំហាត់

១. ចូរសរសេរឈ្មោះបន្ទាត់ខាងក្រោម

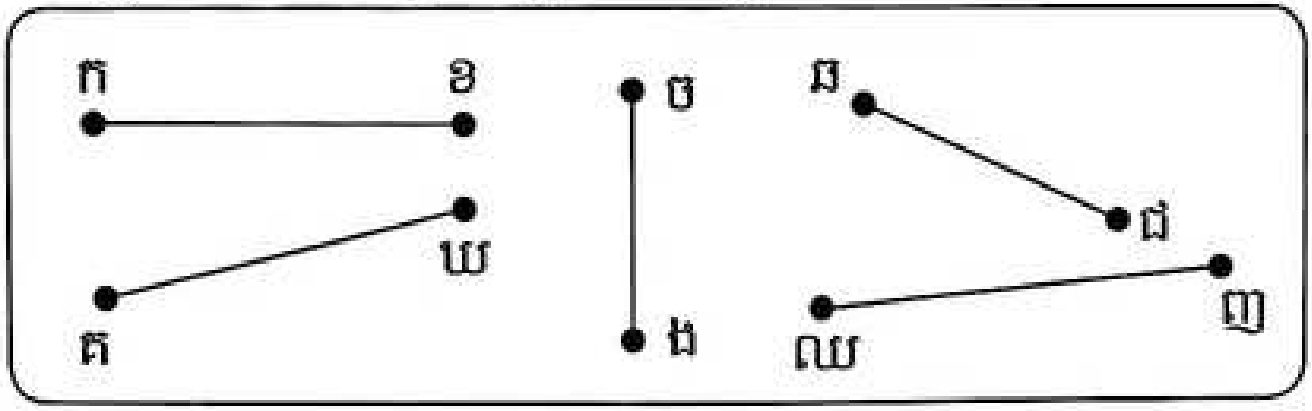

២. ចូរភ្ជាប់ចំណុចដែលបង្កើតបាន

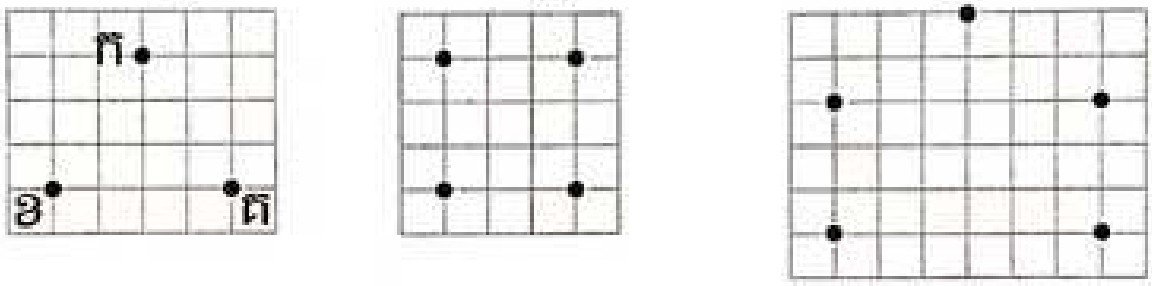

ក. ៣បន្ទាត់ ខ. ៤បន្ទាត់ គ. ៥បន្ទាត់

៣. ចូរភ្ជាប់ចំណុចតាមលំដាប់លេខ

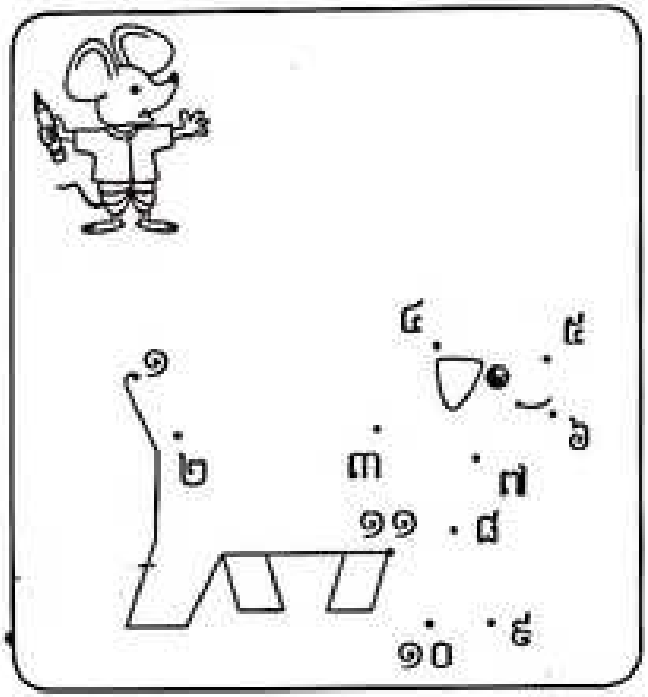

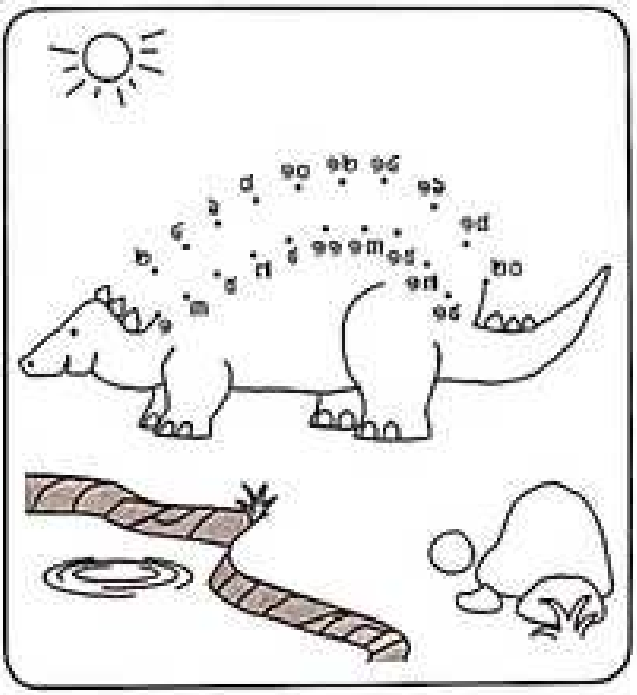

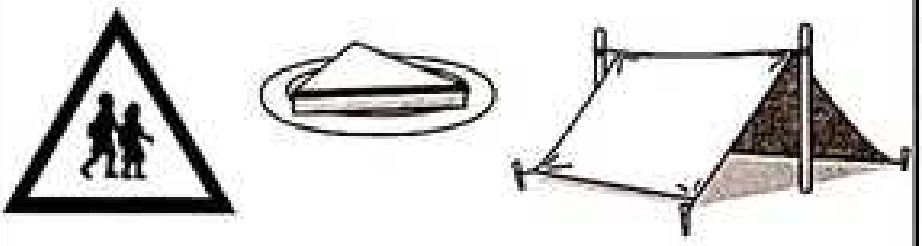

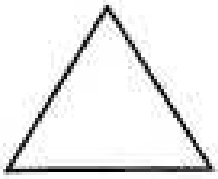

ត្រីកោណ

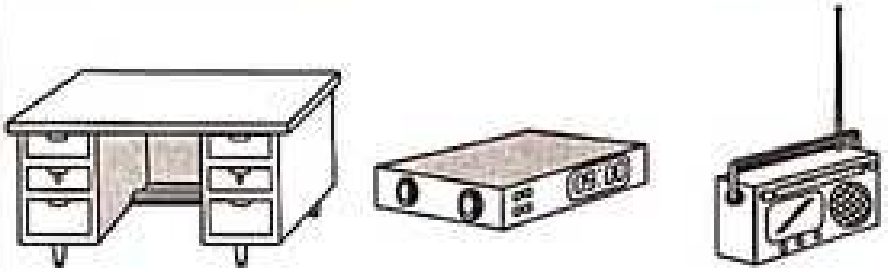

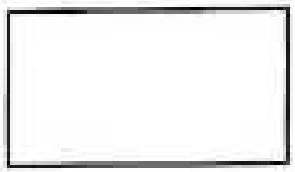

ចតុកោណកែង

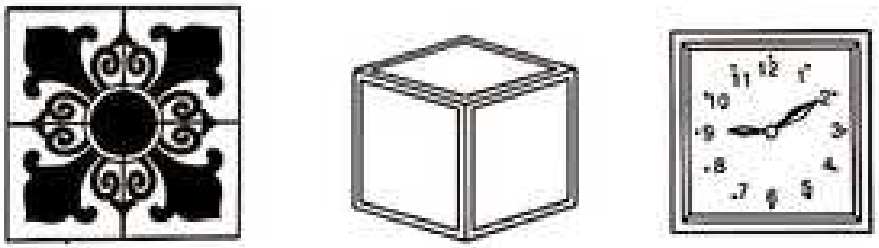

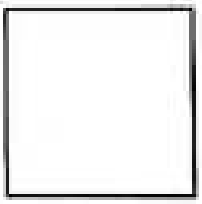

ការេ

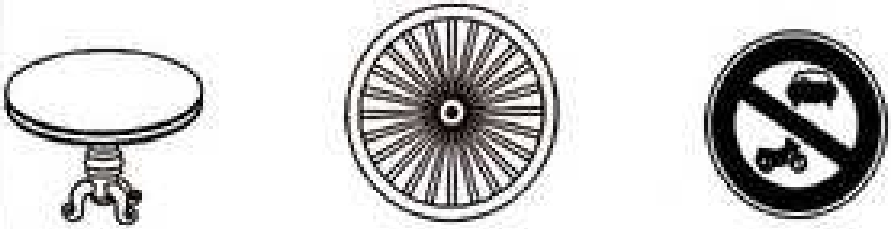

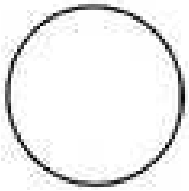

រង្វង់

១. ចូរផ្ទាត់ផ្ទងរាងធរណីមាត្រជាមួយនឹងវត្ថុ

១. 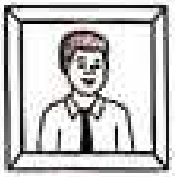	ក. 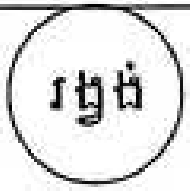	៥. 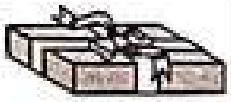
២. 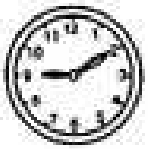	ខ. 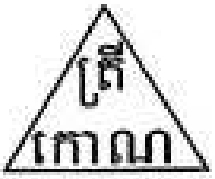	៦. 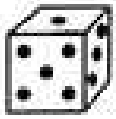
៣. 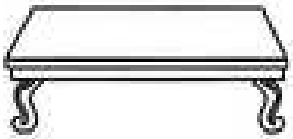	គ. 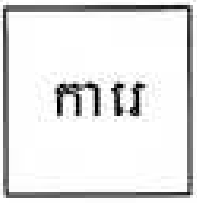	៧. 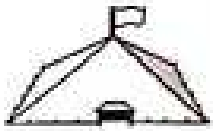
៤. 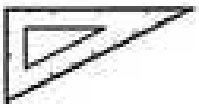	ឃ. 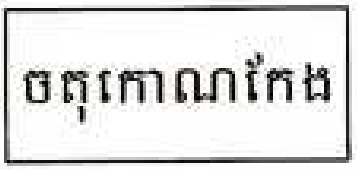	៨. 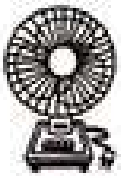

២. សង្កេតមើលលេខនៅក្នុងរូបភាព។ តើមានរាងអ្វីខ្លះដែលបានបង្ហាញដោយលេខនីមួយៗ?

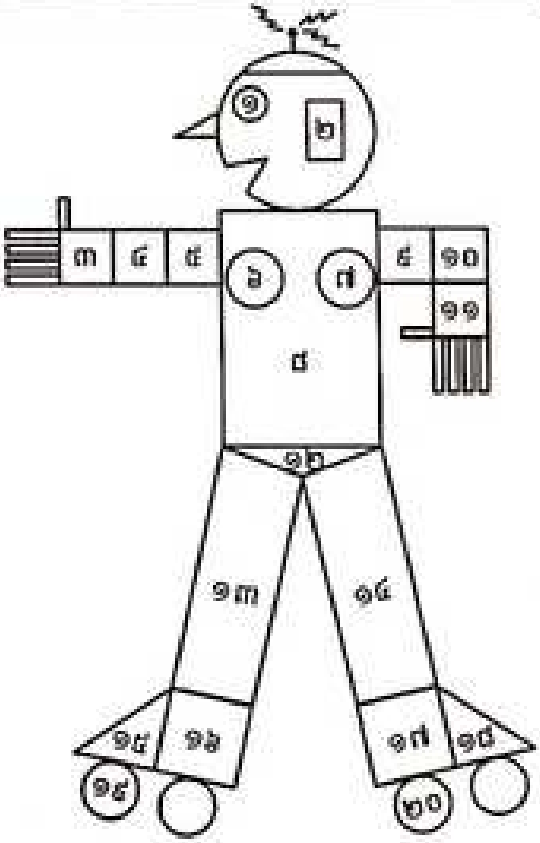

វត្ថុដែលមានវិមាត្របីងាយៗ

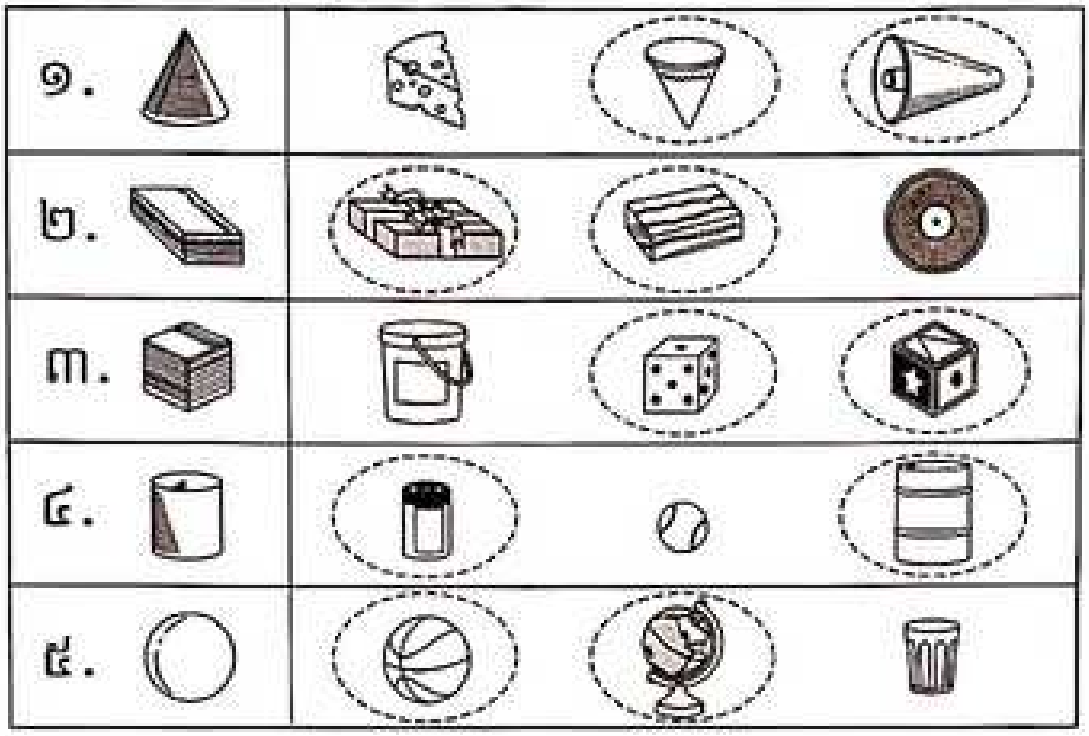

- ភ្ជាប់ ◯ វត្ថុដែលមានទ្រង់ទ្រាយផ្ទួនគ្នា

លំហាត់

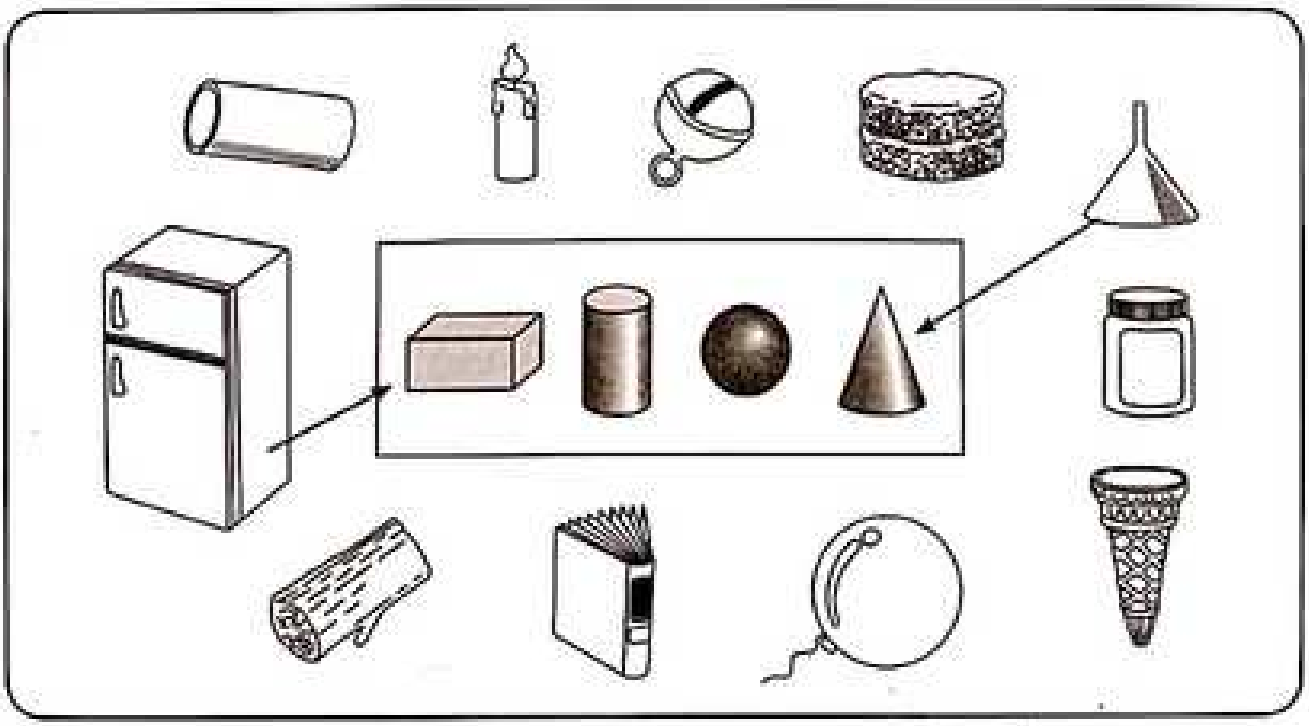

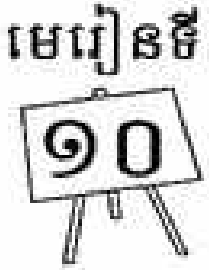

ចូរភ្ជាប់វត្ថុដែលមានទ្រង់ទ្រាយផ្ទួនគ្នា

ចំនួន ១០ ដល់ ២០

ចំនួន ១១ ដល់ ១៥

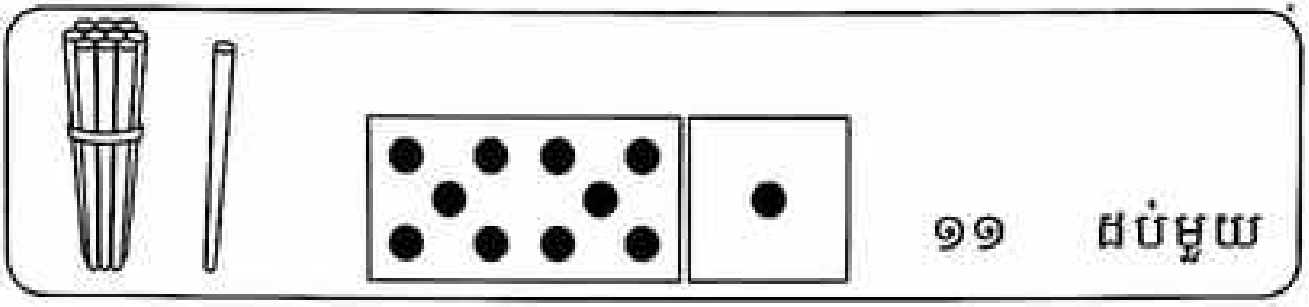

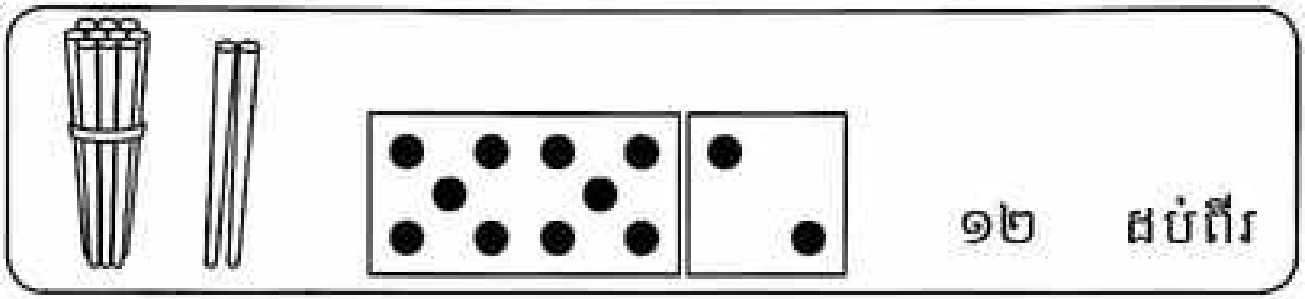

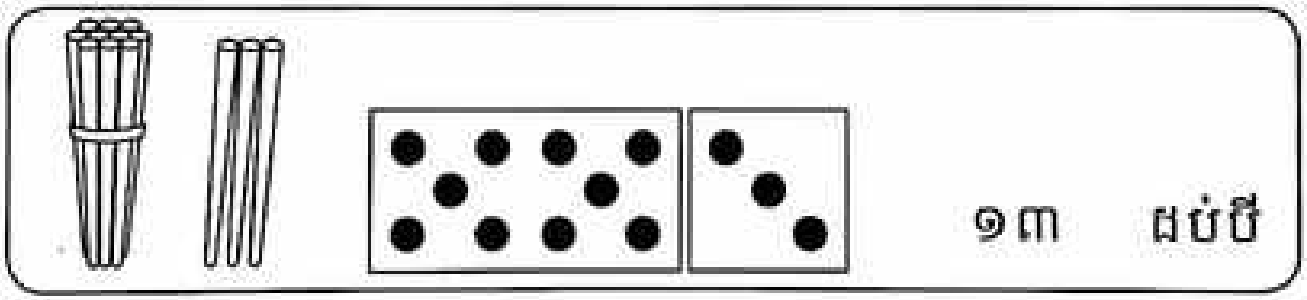

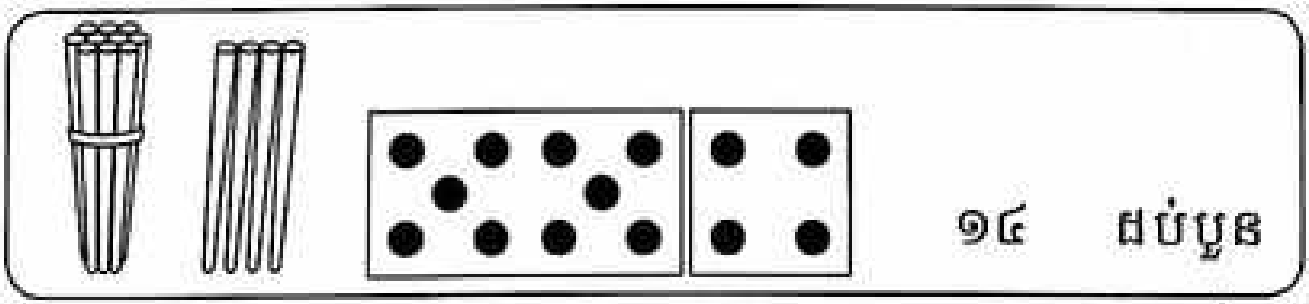

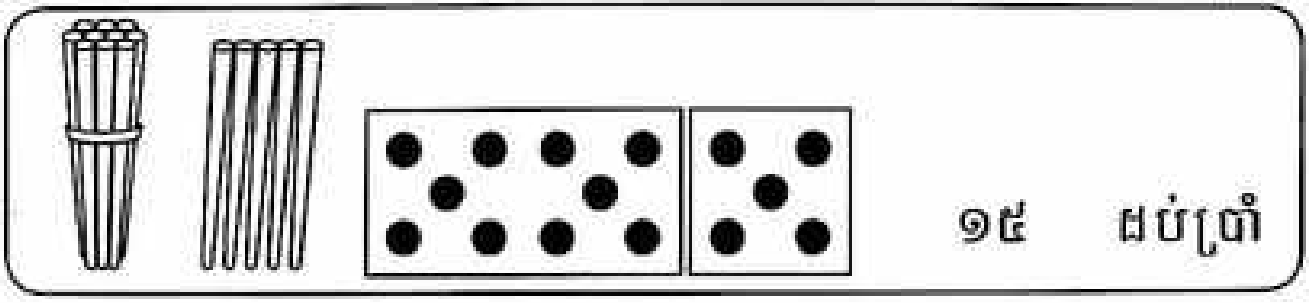

ចំនួន ១៦ ដល់ ២០

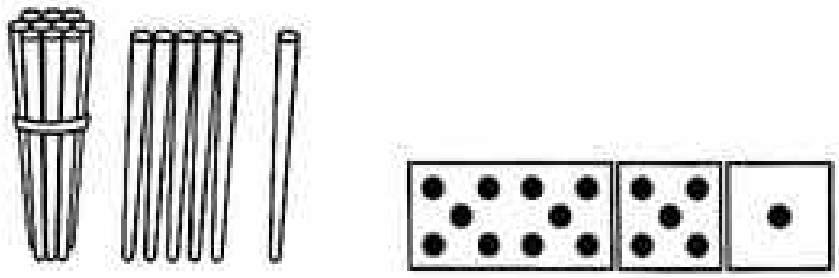

១៦ ដប់ប្រាំមួយ

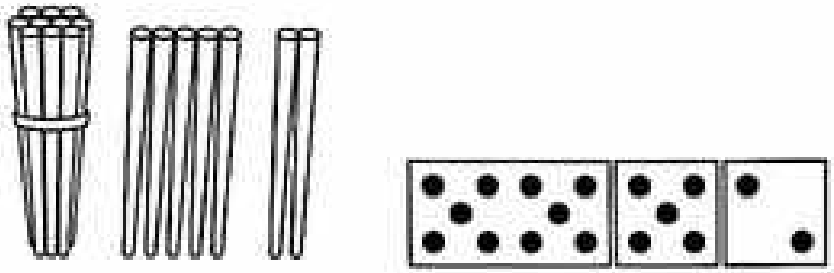

១៧ ដប់ប្រាំពីរ

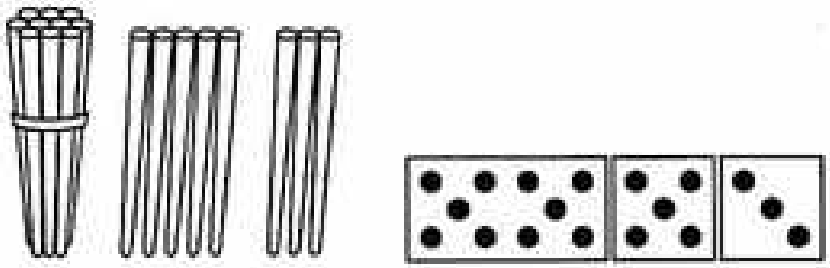

១៨ ដប់ប្រាំបី

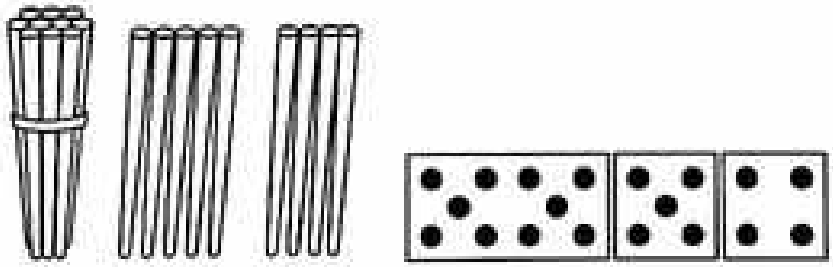

១៩ ដប់ប្រាំបួន

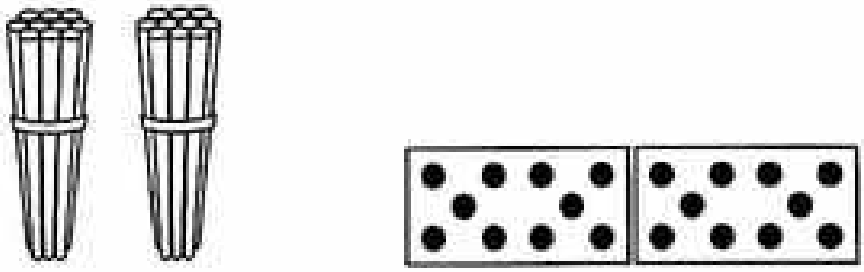

២០ អ្នក

លំហាត់

១. ចូរវង់ចំនួន

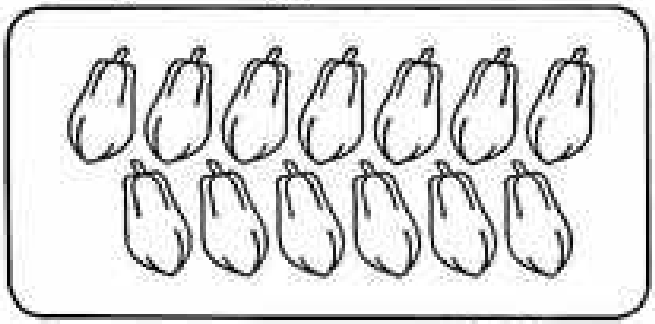

១១ ១២ ១៣

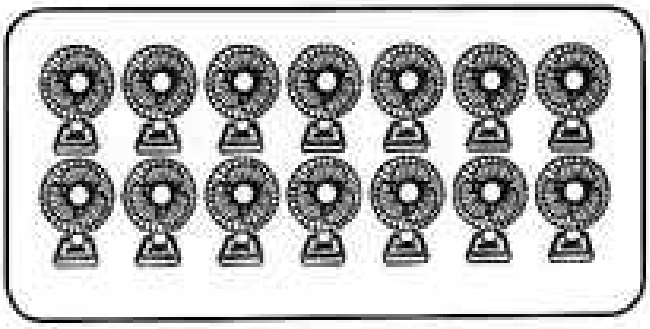

១៣ ១៤ ១៥

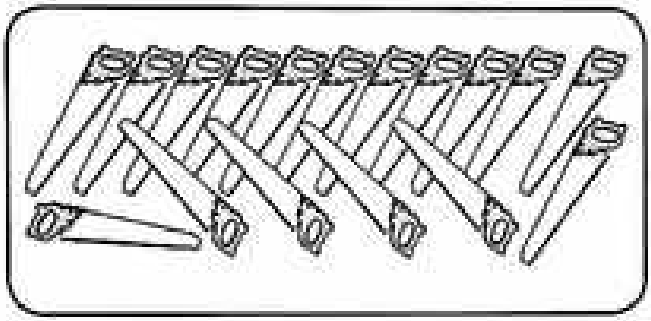

១៧ ១៨ ១៩

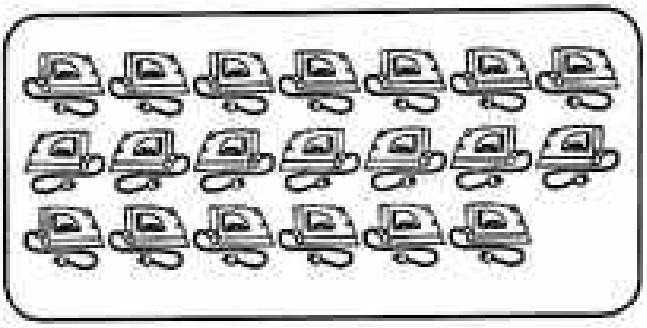

១៨ ១៩ ២០

២. ចូរសរសេរចំនួនក្នុង □

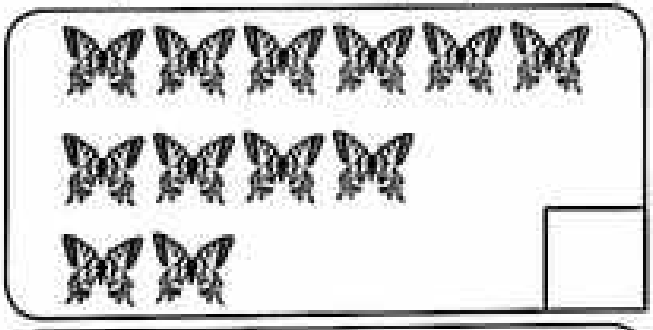

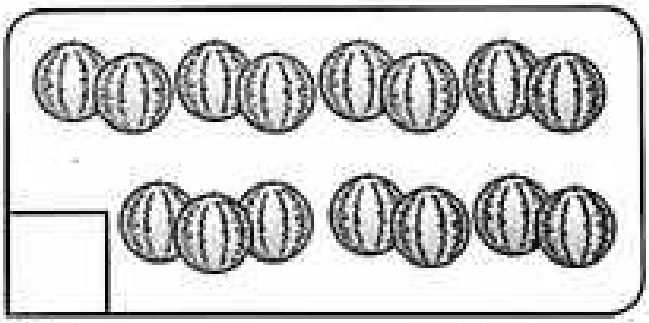

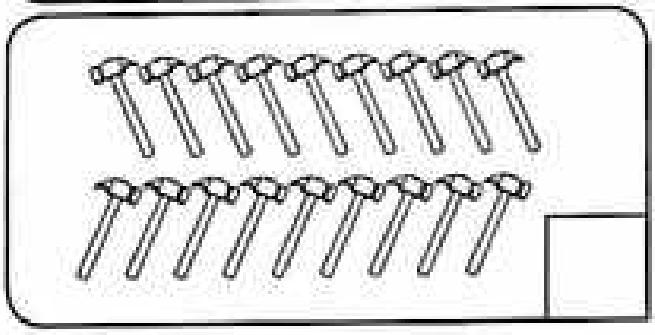

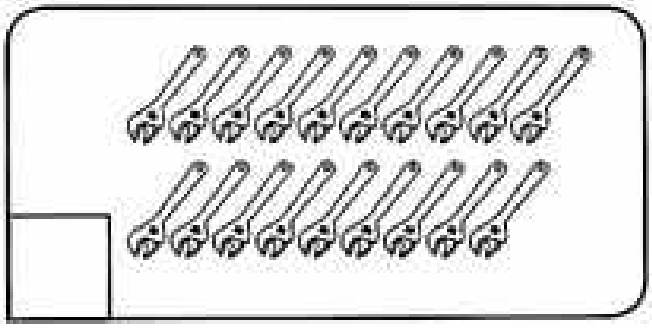

៣. ចូរបំពេញចំនួន

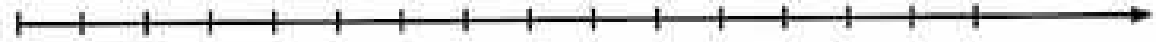

០ ១ ២ ... ១០

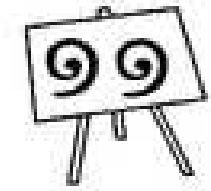

វិធីបូក វិធីដក ចំនួនដល់ ២០

១ វិធីបូកដែលតួមានលេខមួយខ្ទង់

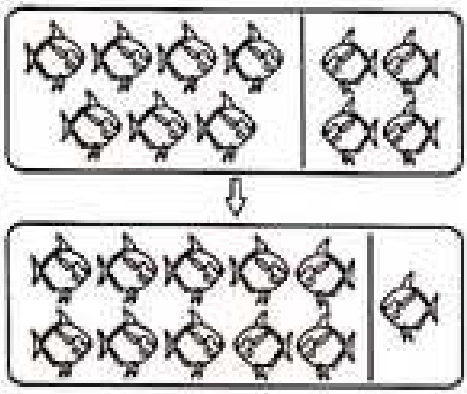

៧ + ៤ = ១១

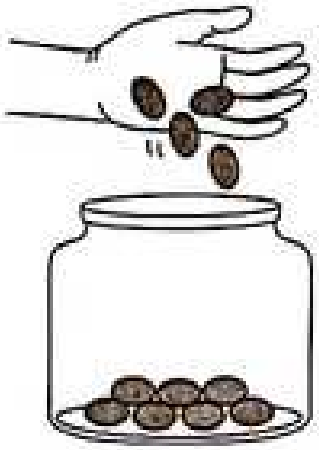

$$\begin{array}{r} ៤ \\ + \; ៧ \\ \hline ១១ \end{array}$$

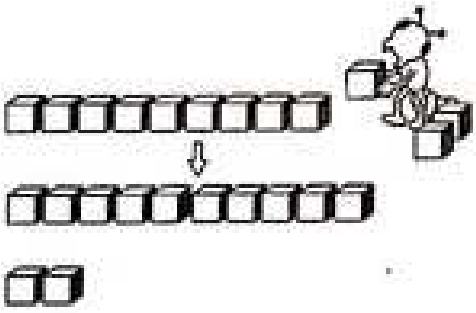

៩ + ៣ = ១២

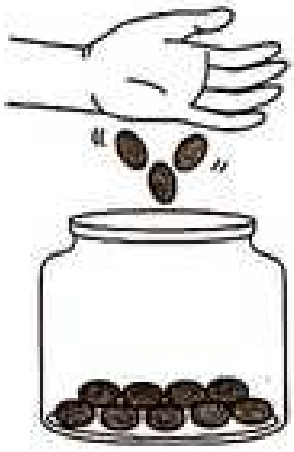

$$\begin{array}{r} ៣ \\ + \; ៩ \\ \hline ១២ \end{array}$$

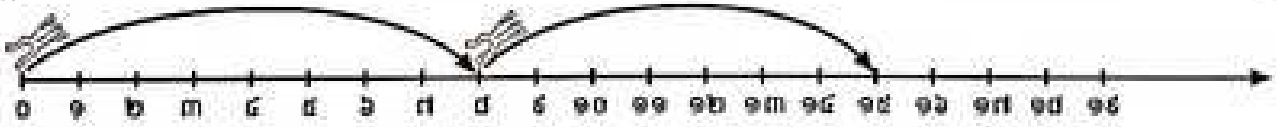

៨ + ៧ = ១៥

លំហាត់

១. ចូរបំពេញចំនួនក្នុង □

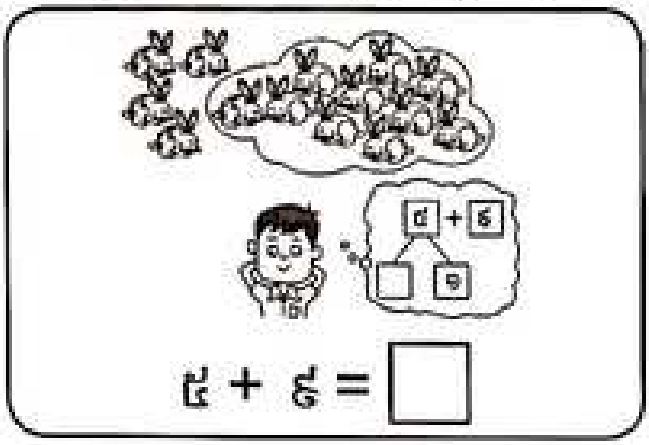

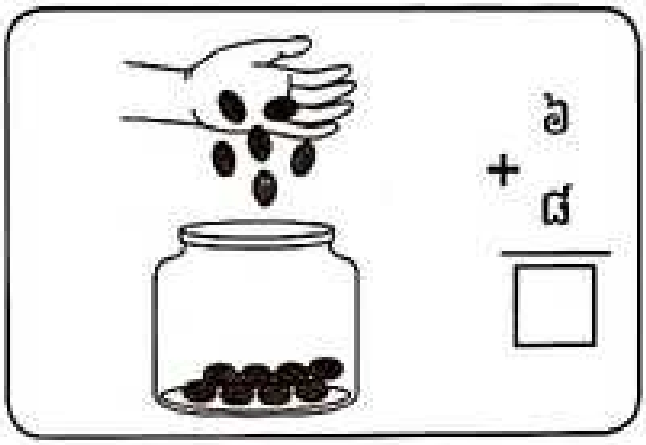

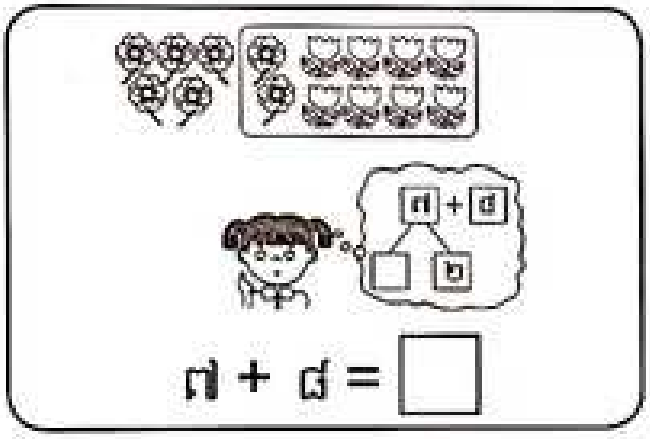

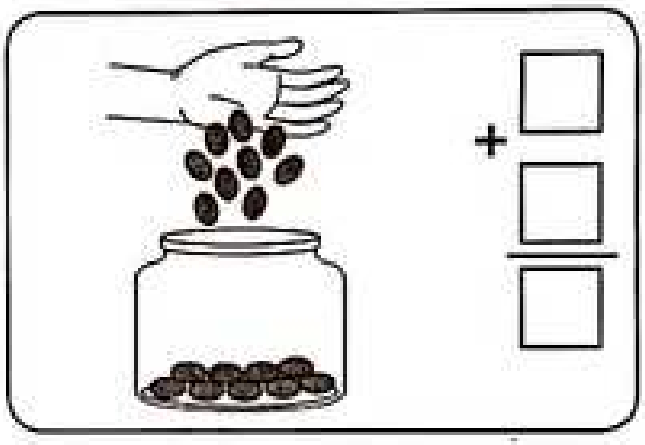

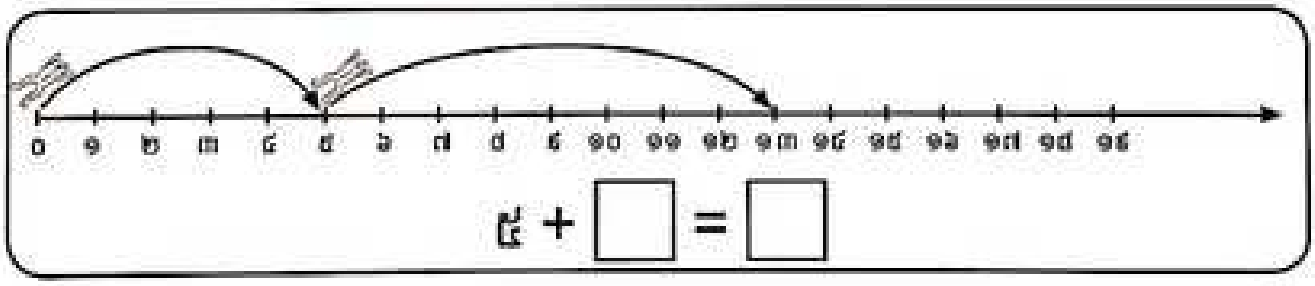

២. ចូររកផលបូក

ក.

+ ៧ ៧ □	+ ៦ ៩ □	៩ + □ ១៨	៧ + □ ១៦

ខ. ៨ + ៤ = □

៩ + ៨ = □

៤ + □ = ១៣

៧ + □ = ១៦

វិធីបូកត្រឹម២០

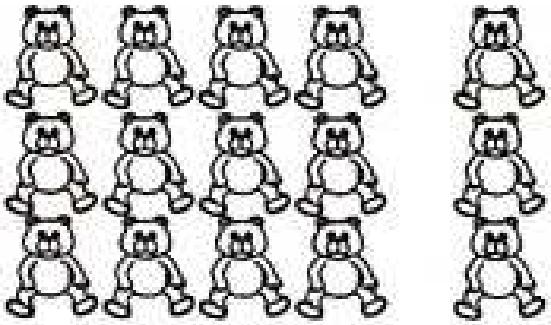

១២ + ៣ = ១៥

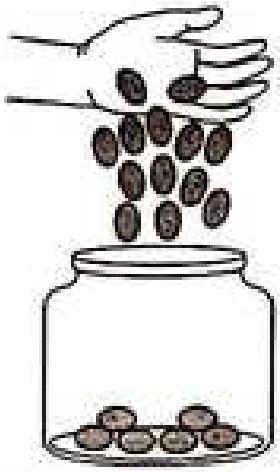

$$\begin{array}{r} ១៣ \\ + \quad ២ \\ \hline ១៥ \end{array}$$

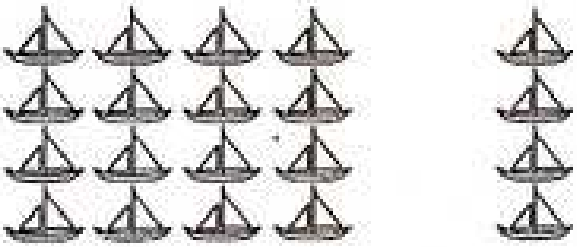

១៦ + ៤ = ២០

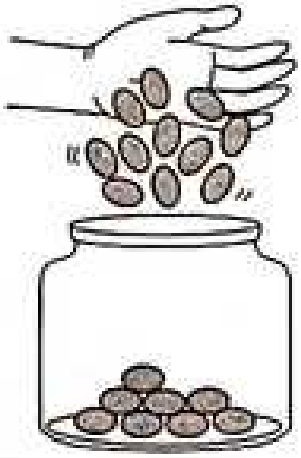

$$\begin{array}{r} ១១ \\ + \quad ៤ \\ \hline ១៥ \end{array}$$

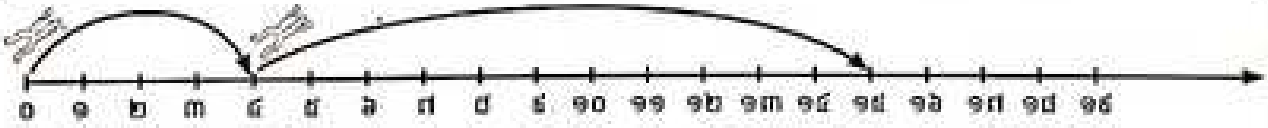

១១ + ២ = ១៣

១. ចូរបំពេញចំនួនក្នុង □

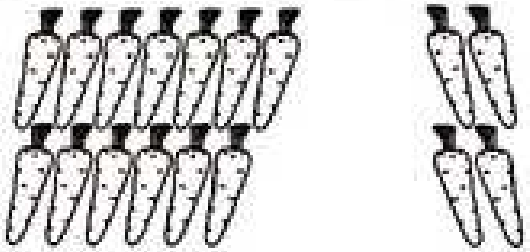

១៣ + ៤ = □

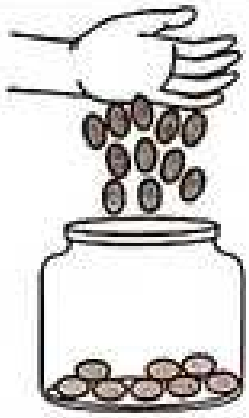

$$\begin{array}{r} ១១ \\ +\ ៨ \\ \hline \square \end{array}$$

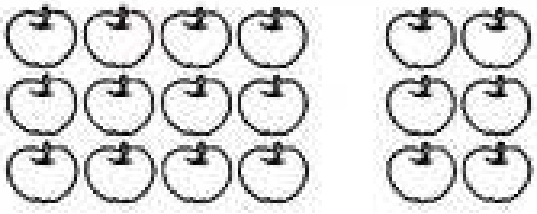

□ + ៦ = □

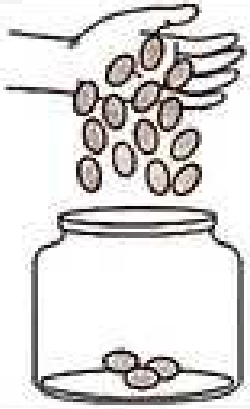

$$\begin{array}{r} ១៤ \\ +\ \square \\ \hline \square \end{array}$$

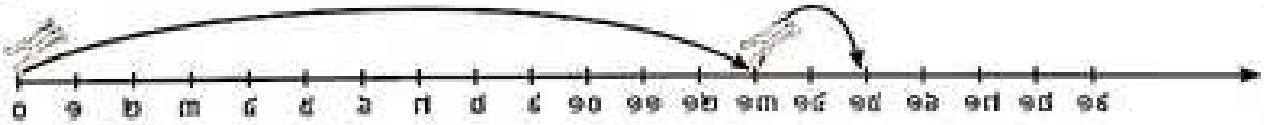

□ + □ = □

២. ចូររកផលបូក

ក. ១០ + ៤ = ...　　១១ + ៥ = ...

១២ + ៦ = ...　　១៣ + ៤ = ...

ខ. $\begin{array}{r} ១៤ \\ +\ ៥ \\ \hline \square \end{array}$　$\begin{array}{r} ១០ \\ +\ ៩ \\ \hline \square \end{array}$　$\begin{array}{r} ១៦ \\ +\ \square \\ \hline ១៩ \end{array}$　$\begin{array}{r} ១៥ \\ +\ \square \\ \hline ១៦ \end{array}$

លំហាត់សាឡើងវិញ

១. ចូរបូកសរុចបំពេញ □

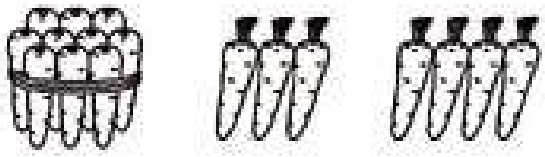

១០ + ៣ + ៤ = □

១១	+១ →	□	+២ →	□
១៣	+២ →	□	+៣	□
១៤	+១ →	□	+៥	□

២. ចូរភ្ជាប់ចម្លើយនិងបំពេញតារាង

ក

៧ + ៥	១៥	១២ + ២
	១៩	
៩ + ៩	១២	១០ + ១០
	១៤	
	១៨	
១៣ + ៦	២០	៩ + ៦

ខ

+	១	២	៣	៤	៥
១០	១១				១៥
១១		១៣			១៦
១២	១៣		១៥		
១៣		១៥		១៧	
១៤	១៥				១៩
១៥		១៧			២០

៣. ចំណាន

ក

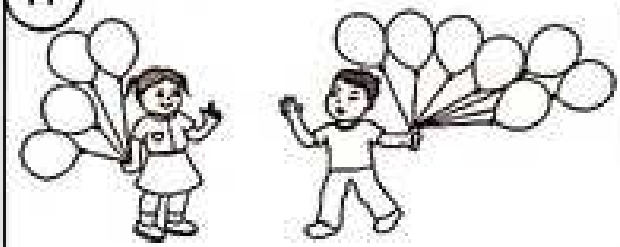

ណារីមានចោងចោង □

សុខាមានចោងចោង □

ចោងចោងទាំងអស់មាន □

ខ

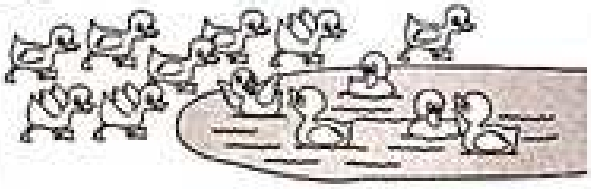

លើគោកមានទា □ ក្បាល

ក្នុងទឹកមានទា □ ក្បាល

ទាទាំងអស់មាន □ ក្បាល

វិធីដកដែលតួនីមួយមានត្រឹម២០

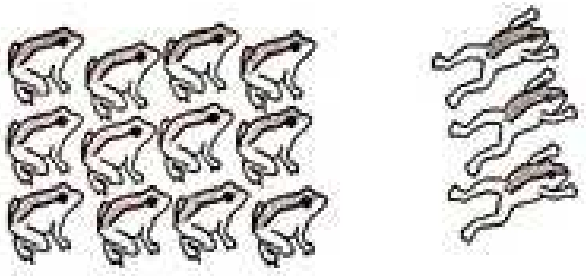

១៥ - ៣ = ១២

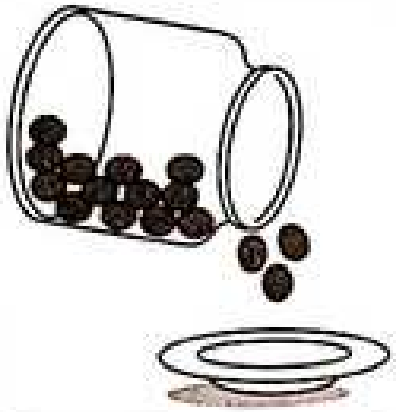

$$\begin{array}{r} ១៦ \\ -\ ៣ \\ \hline ១៣ \end{array}$$

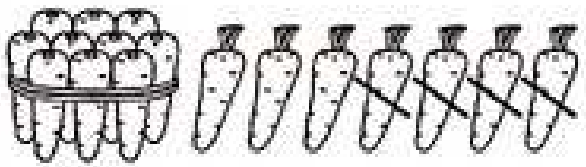

១៧ - ៤ = ១៣

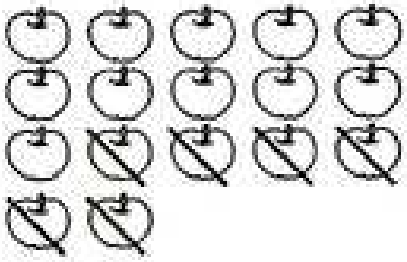

$$\begin{array}{r} ១៧ \\ -\ ៦ \\ \hline ១១ \end{array}$$

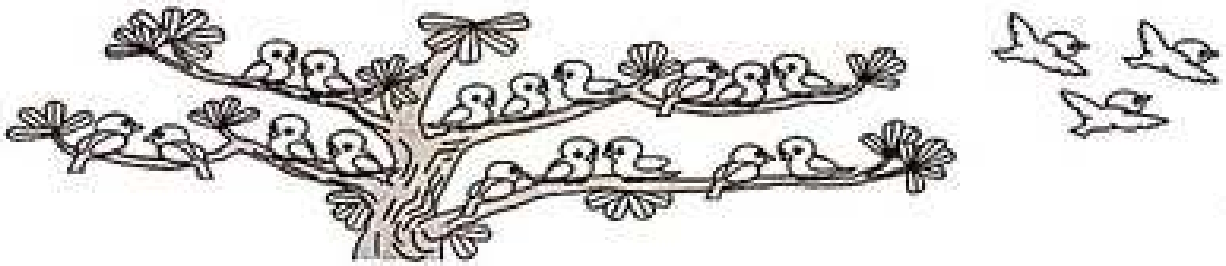

២០ - ៣ = ១៧

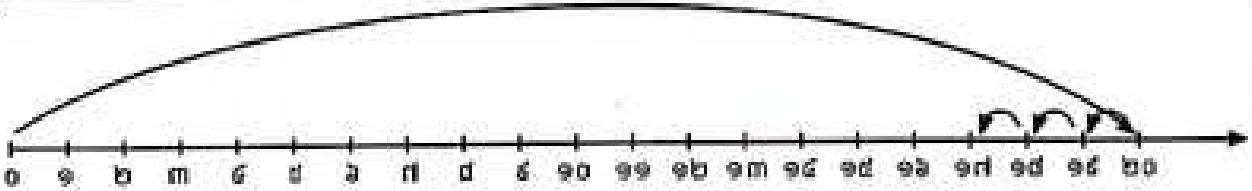

២០ - ៣ = ១៧

ចូរបំពេញចំនួនក្នុង □

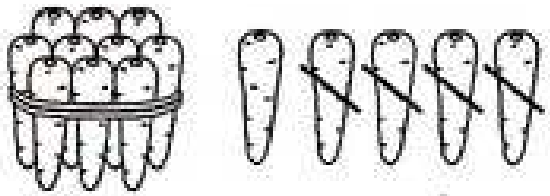

១៥ - ៤ = □

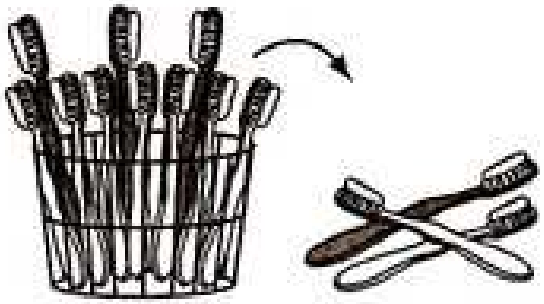

១៣ - ៣ = □

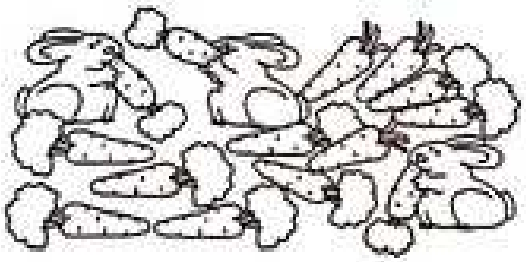

១៤ - ៣ = □

១៥ - ៤ = □

១៧ - ៣ = □

១៦ - □ = ១៣

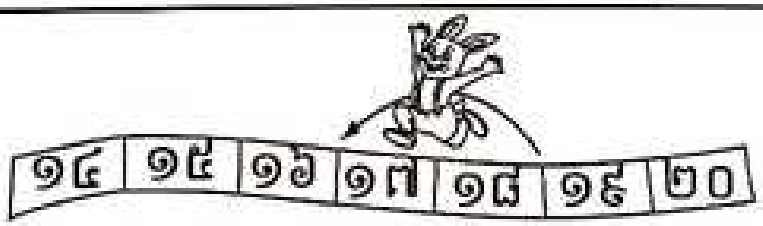

ផកនឹង ១	
១៧	១១
១៨	
១៩	

១៨ - ២ = □

១៦	១៨	១៧	១៥
- ២	- ១	- ៧	- ០
□	□	□	□

លំហាត់សាឡើងវិញ

១. ចូរដកចូលបំពេញ

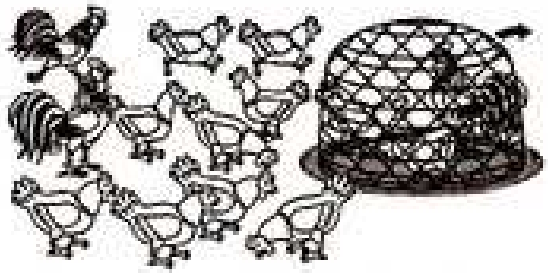

១៤ - ☐ = ☐

១៥	-១ →	☐	-២ →	☐
១៤	-១ →	☐	-៣ →	☐
១៧	-២ →	☐	-៣ →	☐
១៩	-២ →	☐	-៥ →	☐

២. ចូរគូសភ្ជាប់ចម្លើយនិងបំពេញតារាង

ក

១៥ - ១	១៣	១៩ - ៣
	១៥	
១៨ - ១	១៤	១៧ - ២
	១៦	
	១៧	
១៦ - ៣	១២	១៤ - ២

ខ

-	១	២	៣	៤	៥
១៥	១៤		១២		១០
១៦		១៤			
១៧	១៦			១៣	
១៨		១៦			១៣
១៩		១៧		១៥	

៣. ចំណោទ

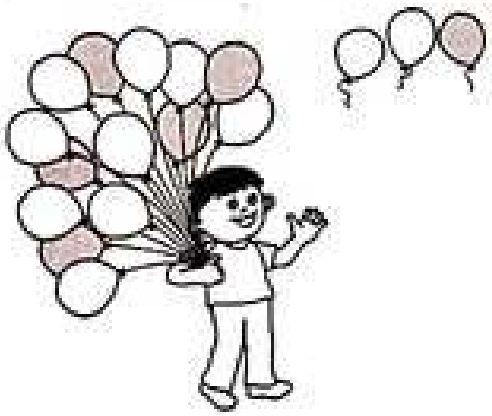

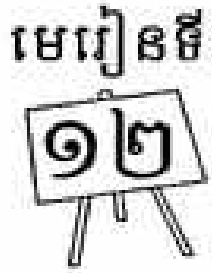

ស៊ីថាមានចាំងចាំងចំនួន ☐

ចាំងចាំងហោះអស់ចំនួន ☐

ចាំងចាំងនៅសល់ចំនួន ☐

☐ - ☐ = ☐

ប្រវែង

វែង ខ្លី

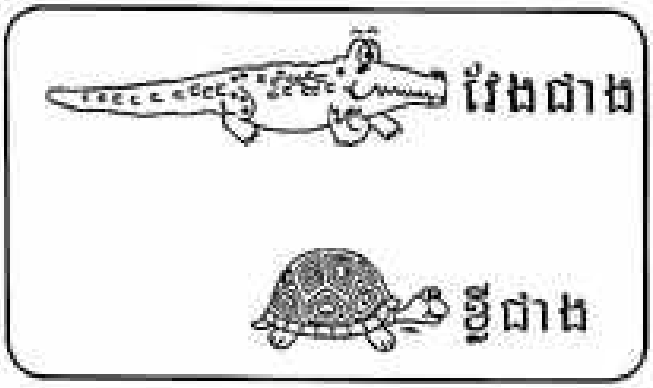

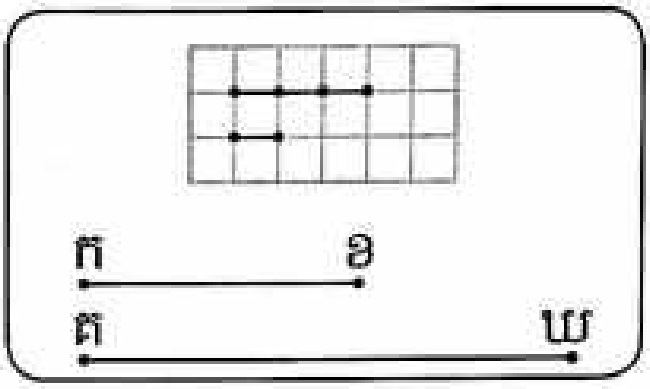

ខ្ពស់ ទាប

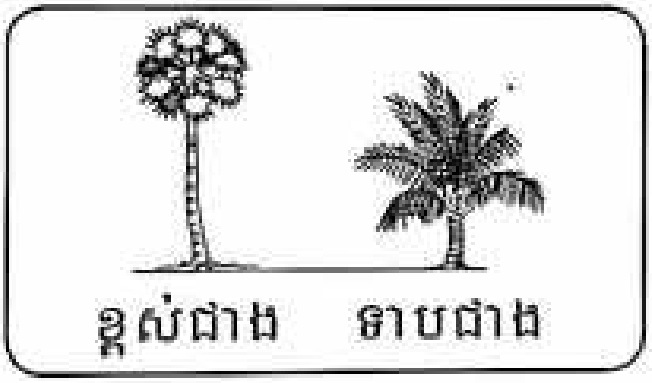

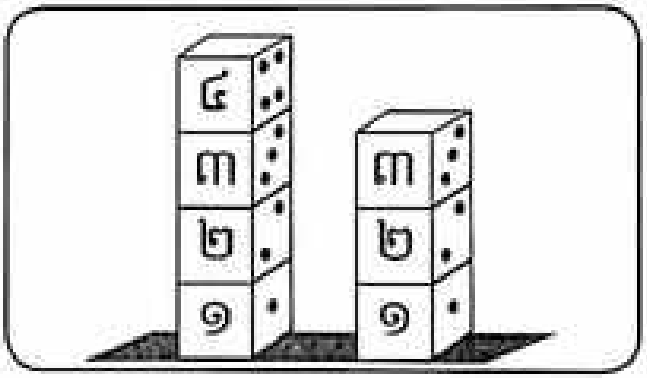

ប្រៀបធៀប

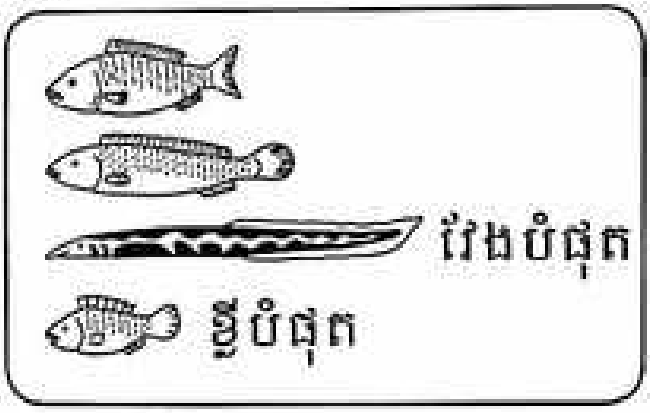

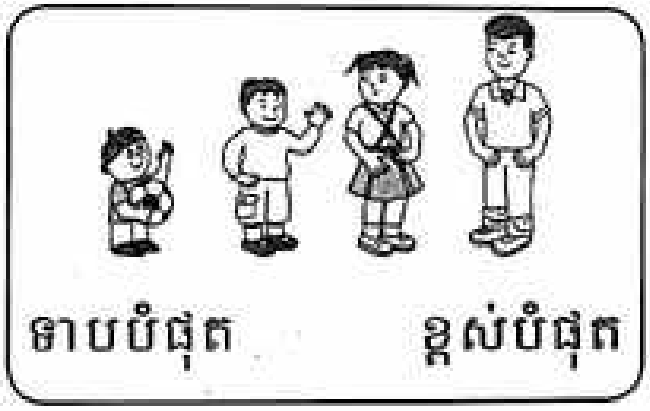

រាស់ប្រវែង

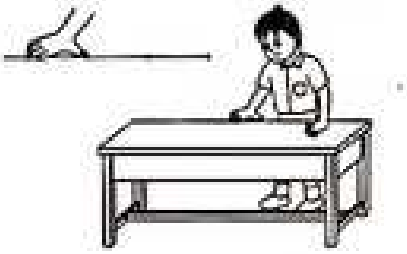

រាស់ដោយប្រើចំអាម

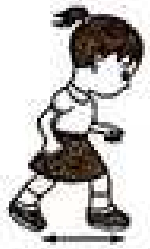

រាស់ដោយប្រើជំហាន

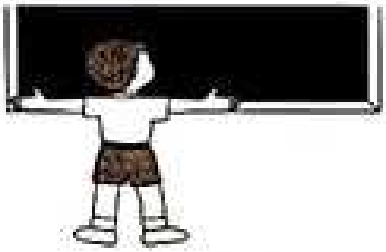

រាស់ដោយប្រើល្អាម

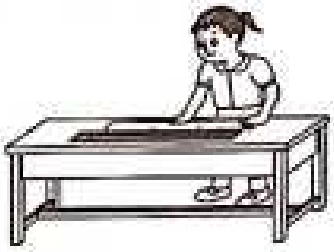

រាស់ដោយប្រើបន្ទាត់ក្រិត

ប្រៀបធៀបប្រវែង

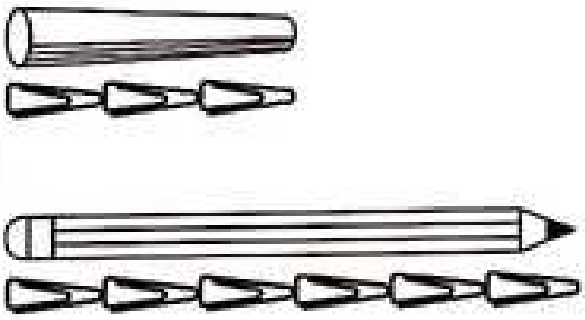

ខ្មៅដៃវែងជាង
ឌីសពណ្ណាប

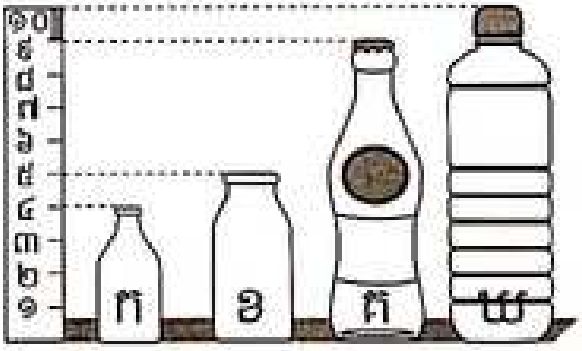

- ដបកមានប្រវែង៤ក្រិត
- ដបខមានប្រវែង៥ក្រិត
- ដបគមានប្រវែង៩ក្រិត
- ដបឃមានប្រវែង១០ក្រិត

លំហាត់

ចូរបំពេញលេខក្នុង ☐

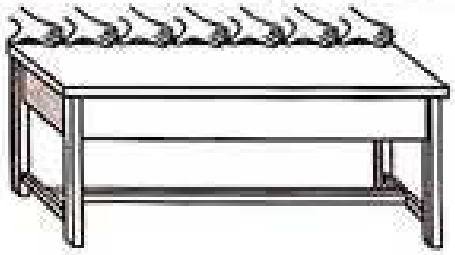

☐ ចំអាម

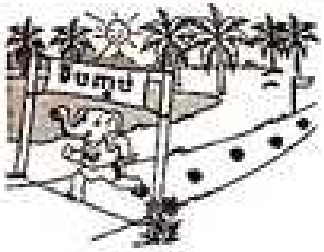

☐ ដំហាន

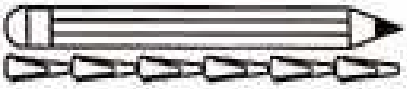

ខ្មៅដៃមានប្រវែង ☐ ឃ្នាប

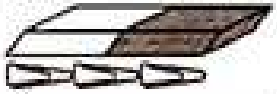

ដំរលុបមានប្រវែង ☐ ឃ្នាប

ខ្មៅដៃវែងជាងដំរលុប ☐ ឃ្នាប

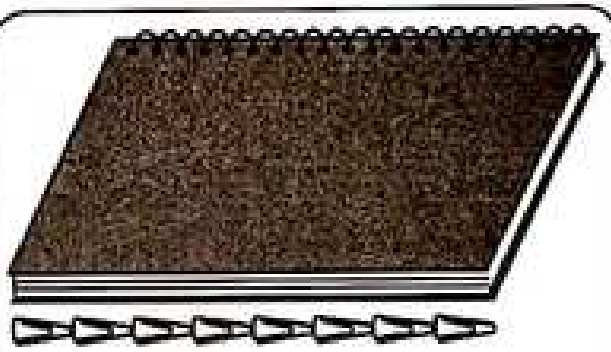

សៀវភៅមានប្រវែង ☐ ឃ្នាប

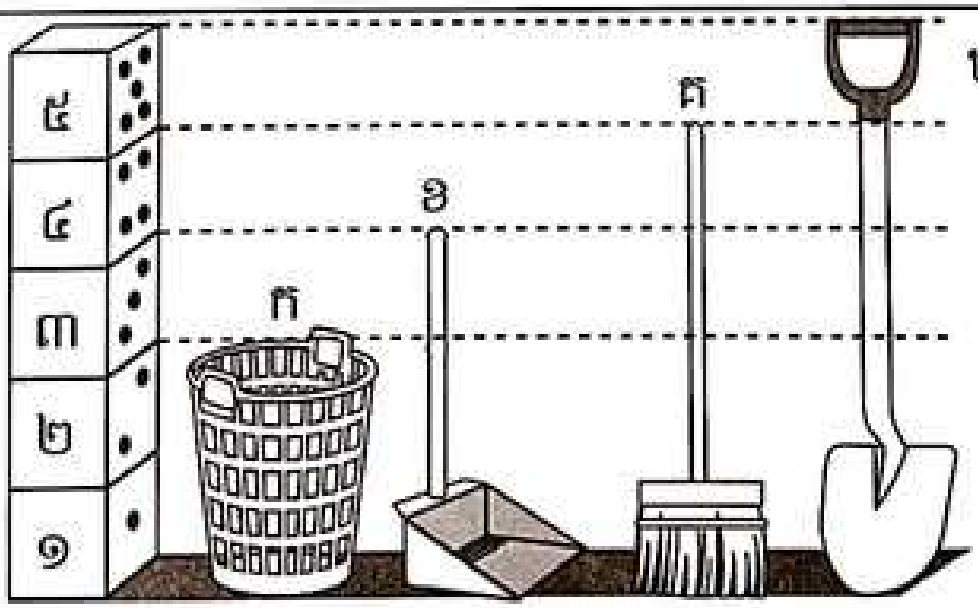

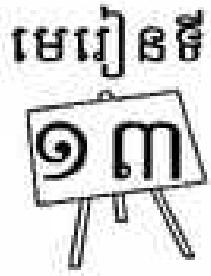

ក. មាន ☐ ២ ☐ ប្រអប់

ខ. មាន ☐ ☐ ប្រអប់

គ. មាន ☐ ☐ ប្រអប់

ឃ. មាន ☐ ☐ ប្រអប់

ទម្ងន់

ធ្ងន់ ស្រាល

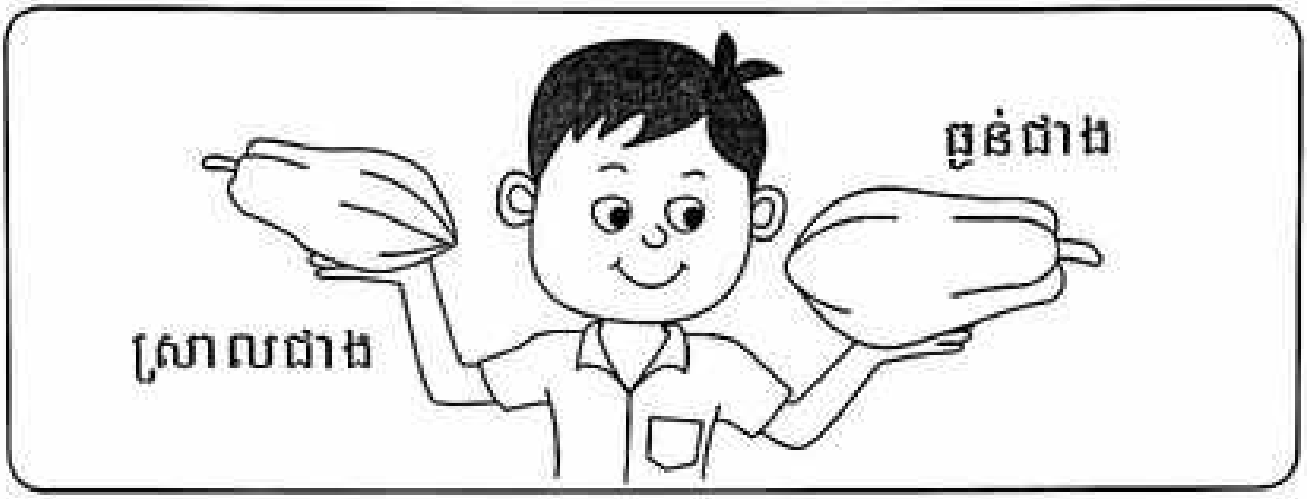

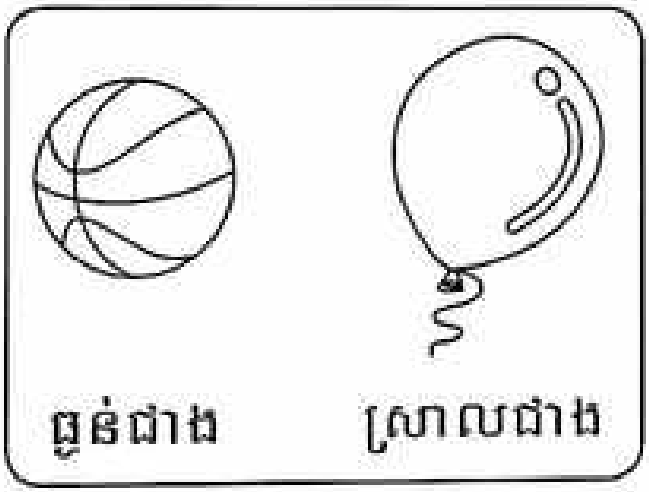

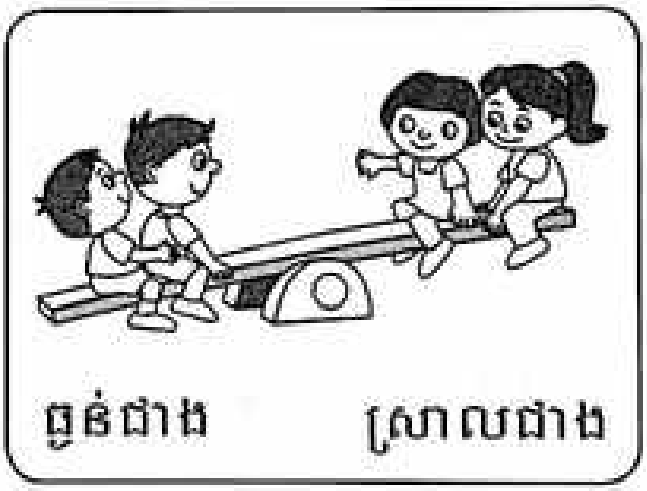

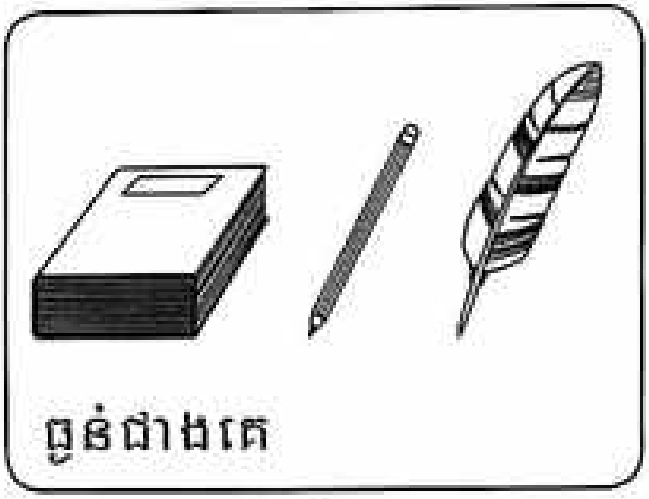

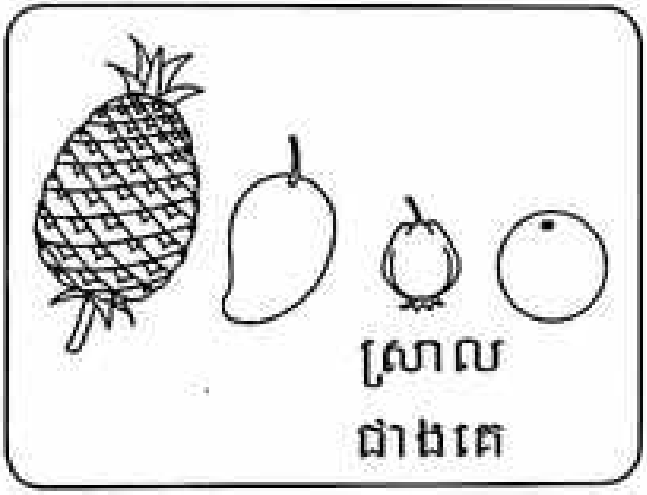

ការថ្លឹងទម្ងន់

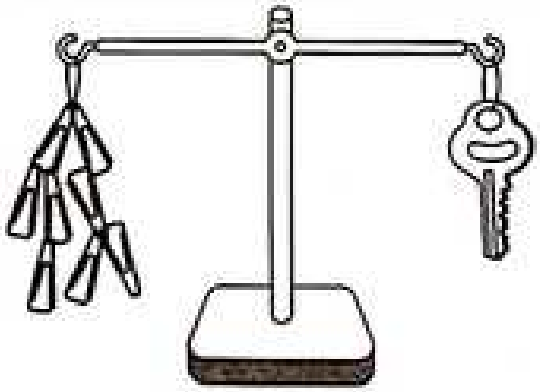

ឃ្នាបជមានទម្ងន់ស្មើនឹងកូនសោ១

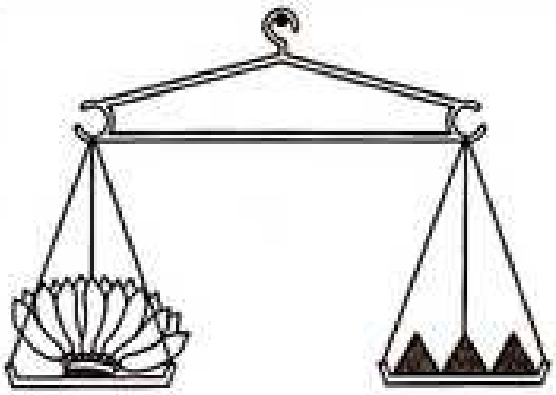

ចេកមានទម្ងន់ស្មើនឹង៣ខ្ពាត

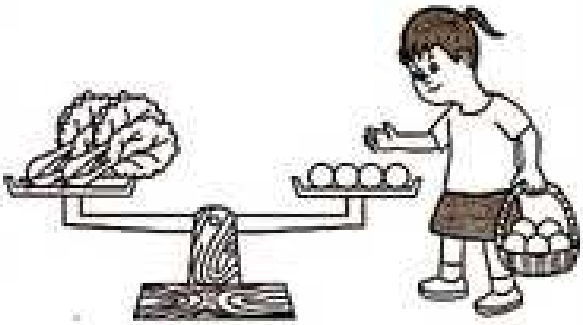

ស្ពៃមានទម្ងន់ស្មើនឹងឃ្លី៤

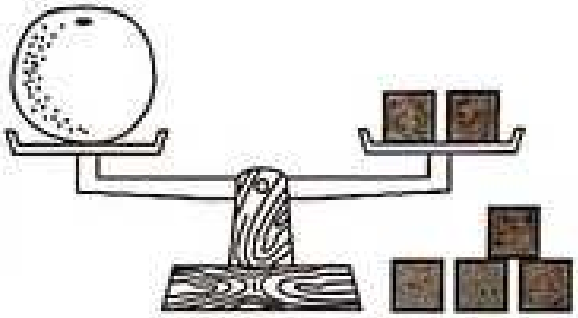

ក្រូចមានទម្ងន់ស្មើនឹង២ខ្ពាត

ការថ្លឹងទំងន់ដោយប្រើជញ្ជីង

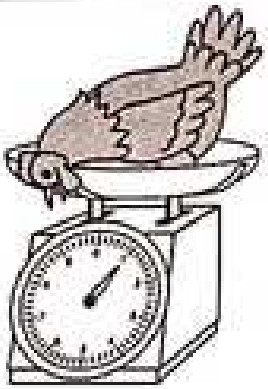

១គីឡូក្រាម

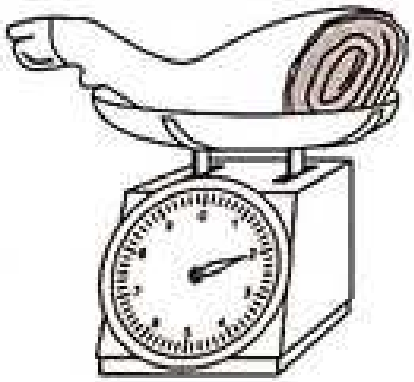

២គីឡូក្រាម

លំហាត់

១. ចូរបំពេញចំនួនក្នុង ☐ តាងរូបខាងក្រោម

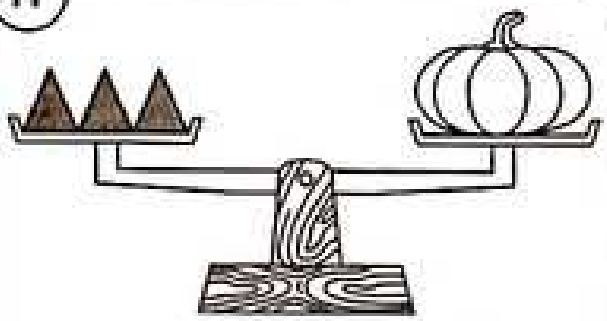

ក

ណ្តៅមានទម្ងន់ស្មើនឹង ☐ ខ្ពាត

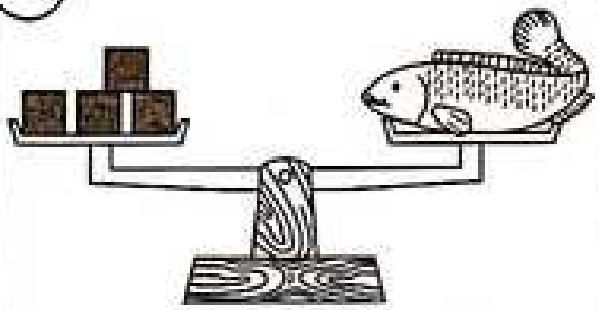

ខ

ក្រឹមានទម្ងន់ស្មើនឹង ☐ ខ្ពាត

២. ចូរប្រៀបធៀបទម្ងន់ដោយប្រើពាក្យ“ធ្ងន់ជាងស្រាលជាង”

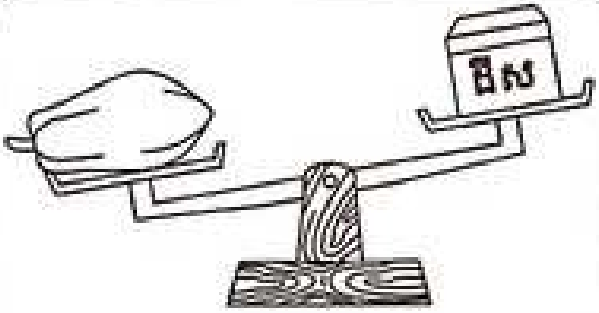

ផ្ទៃល្ហុង.....ប្រអប់ឌីស

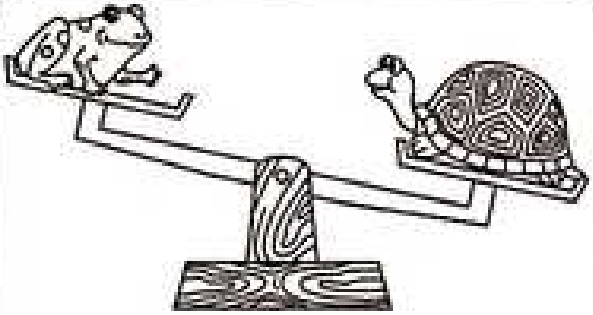

កង្កែប.....អណ្តើក

៣. ចូរពិនិត្យមើលផលញ្ជីងរួចប្រាប់ទម្ងន់

ក

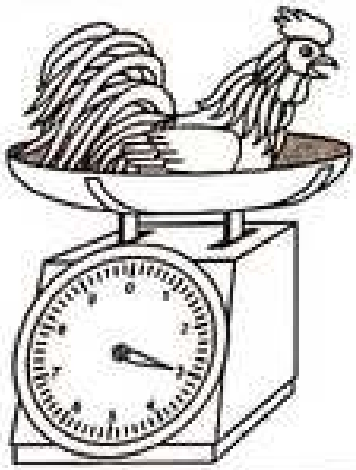

ខ

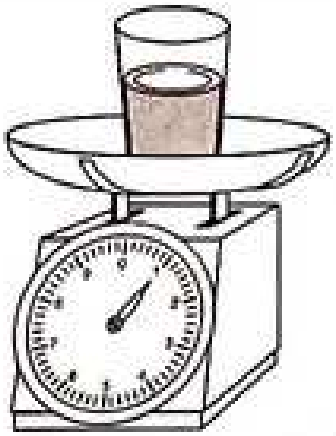

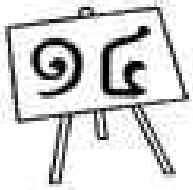

ចំណុះ

ការប្រៀបធៀបចំណុះ

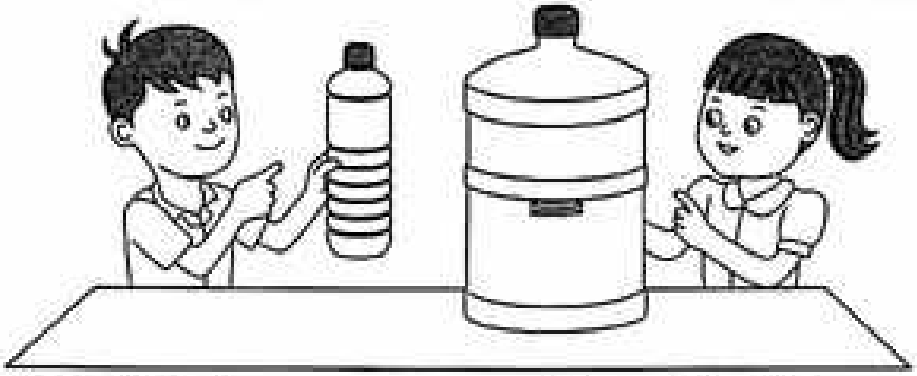

ចំណុះតិចជាង ចំណុះច្រើនជាង

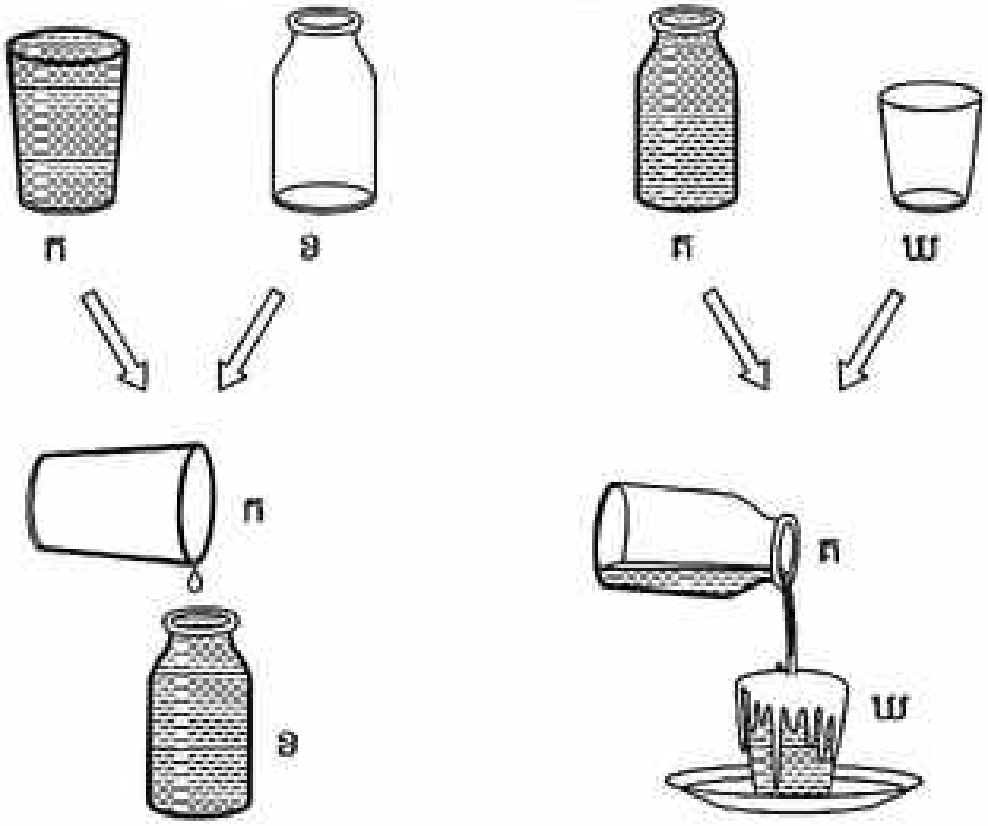

ចំណុះកែវ ក ស្មើនឹងរង ខ ចំណុះរង ค ច្រើនជាងកែវ ឃ

ការវាស់ចំណុះ

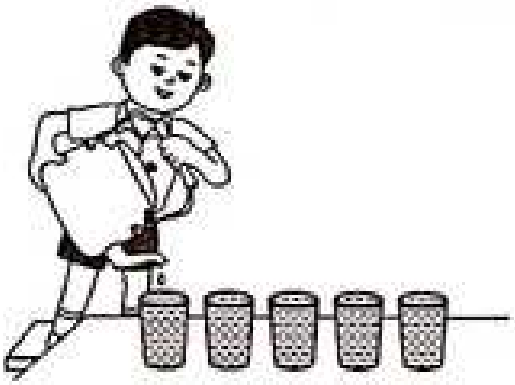

កំសៀវទឹកមានចំណុះស្មើនឹង៥កែវធ្លាត

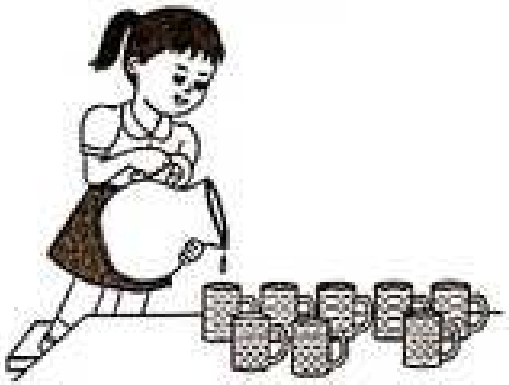

ចូទឹកមានចំណុះស្មើនឹង៨កែវធ្លាត

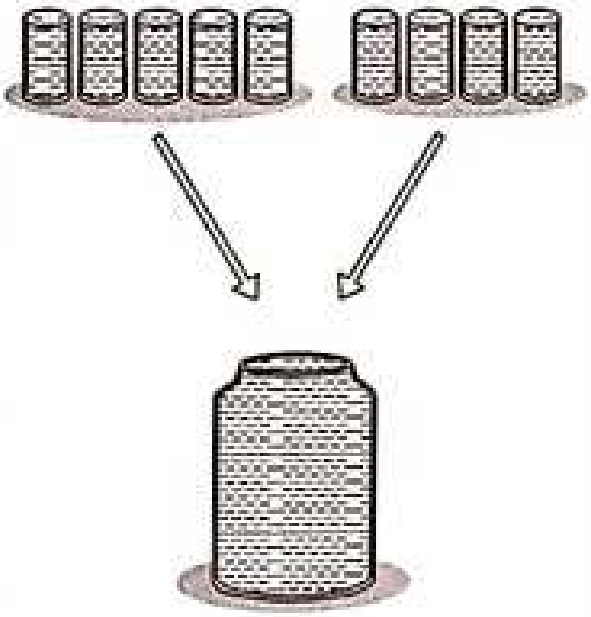

កែវនេះមានចំណុះស្មើនឹង៩កែវធ្លាត

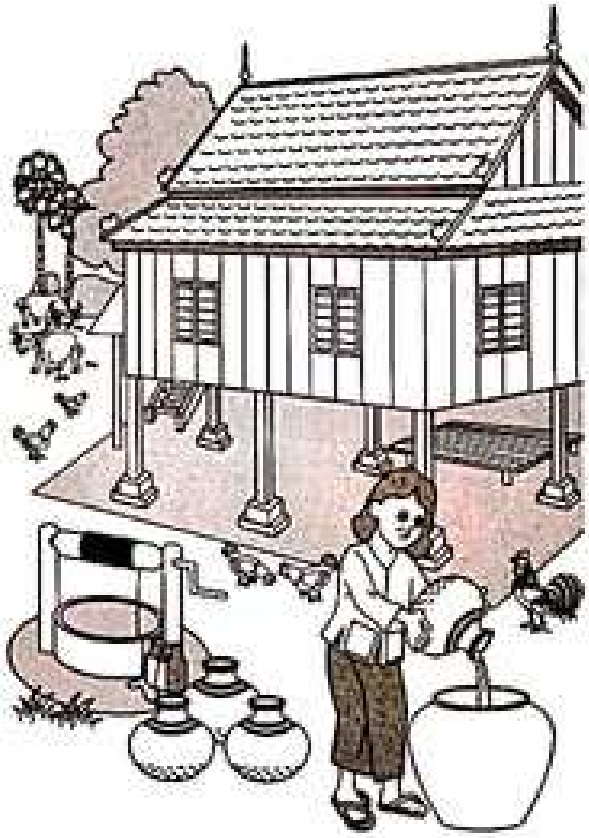

ពាងទឹកនេះមានចំណុះស្មើនឹង៤ក្រម

លំហាត់

១. ចូរបំពេញចំនួនតាម ...

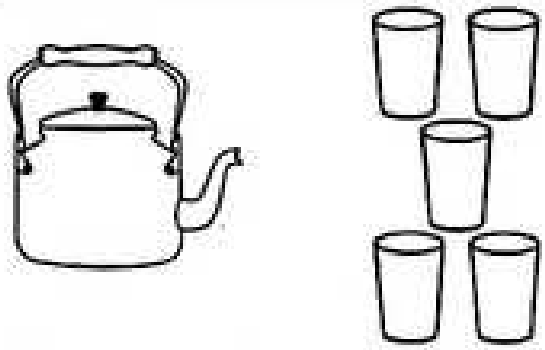

មានចំណុះស្មើនឹង...កែវខ្ពាត

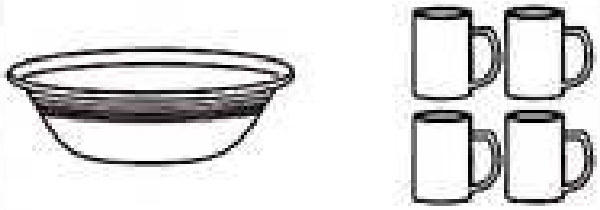

មានចំណុះស្មើនឹង...កែវខ្ពាត

២. ចូរបំពេញចំនួនក្នុង □

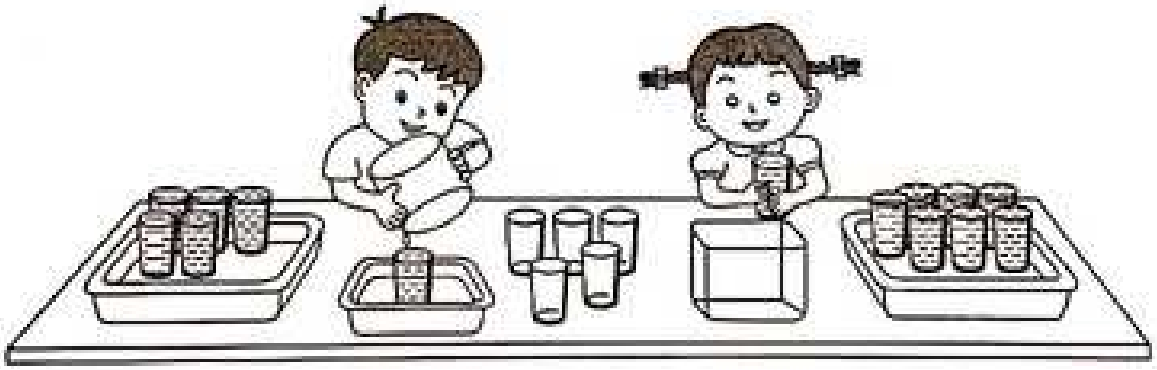

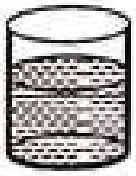

ឃ្លាកាល់ពាន⇨ 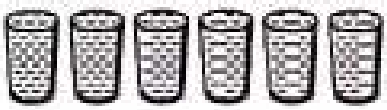 □ កែវ

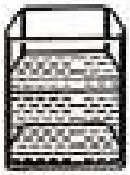

ទារីកាល់ពាន⇨ 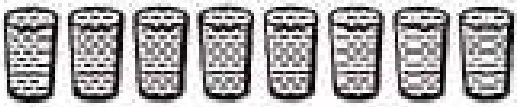 □ កែវ

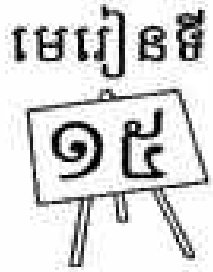

ចំណុះទឹកទារីកាល់ពានច្រើនជាងចំណុះទឹកឃ្លាកា □ កែវ

ពេលវេលា

ថ្ងៃ យប់

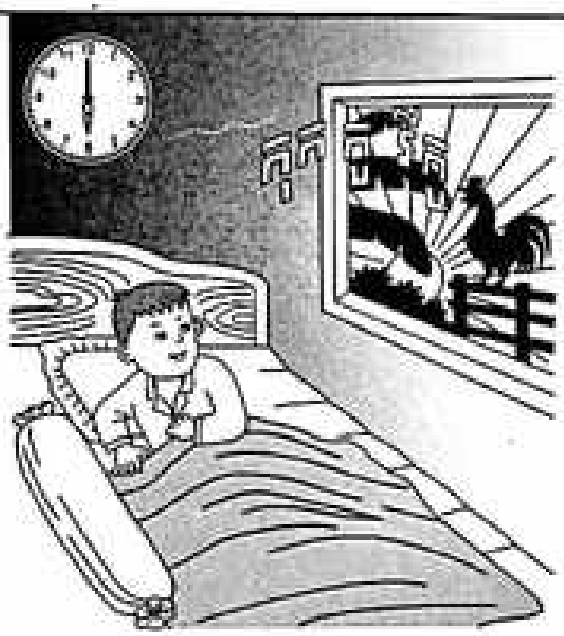

ពេលព្រឹក

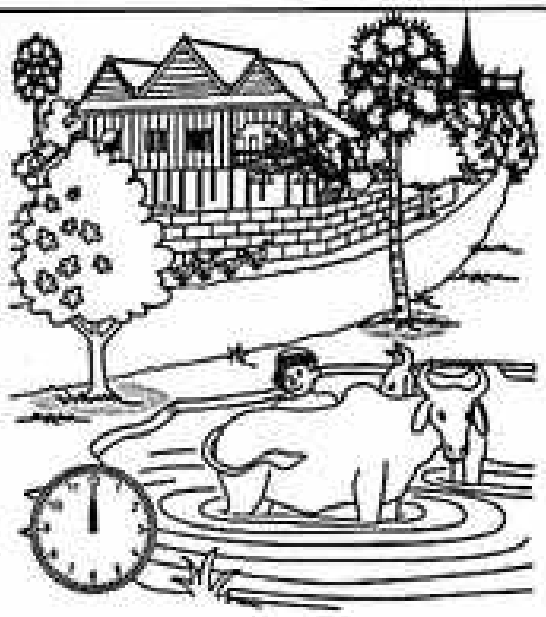

ពេលថ្ងៃត្រង់

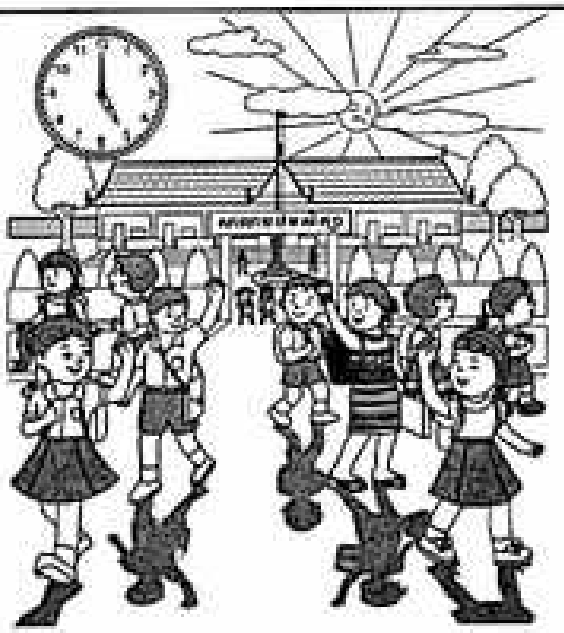

ពេលល្ងាច

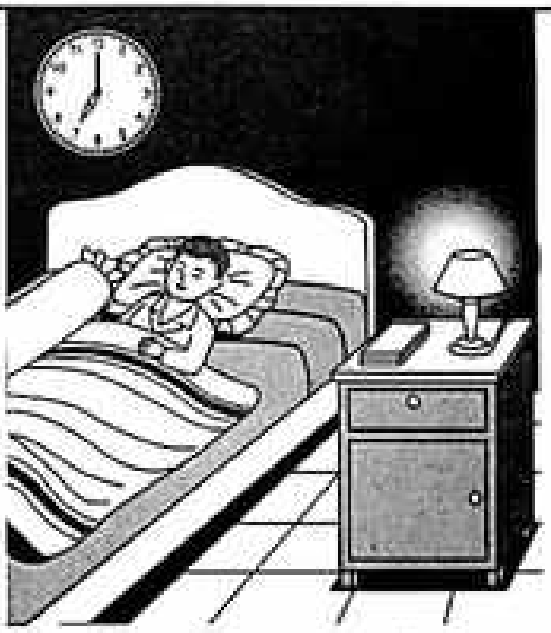

ពេលយប់

ការអានម៉ោង

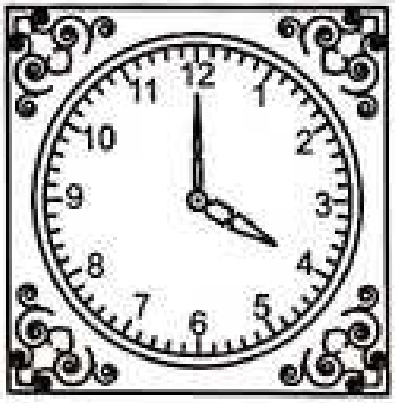

ម៉ោង៤គត់

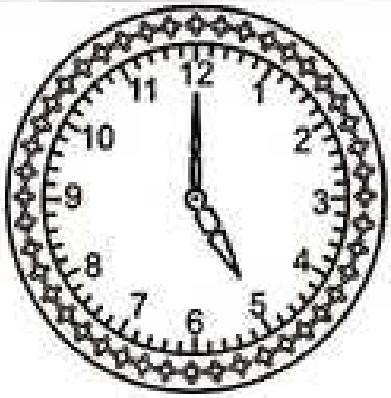

ម៉ោង៥គត់

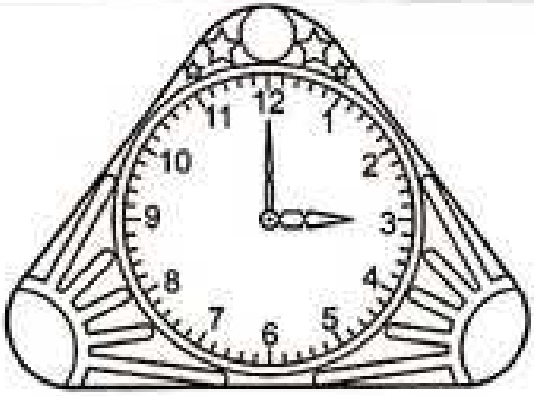

ម៉ោង៣គត់

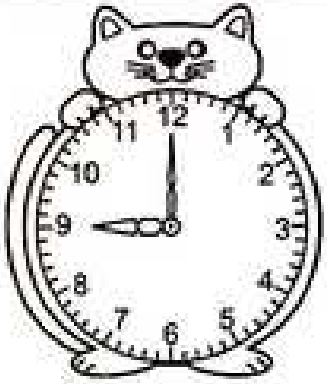

ម៉ោង៩គត់

ការប្រាប់ពេលវេលា

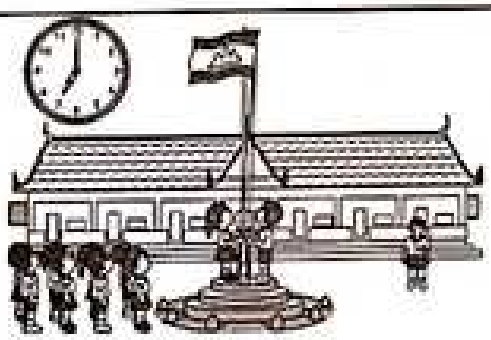

ម៉ោង៧ព្រឹក
សិស្សគោរពទង់ជាតិ

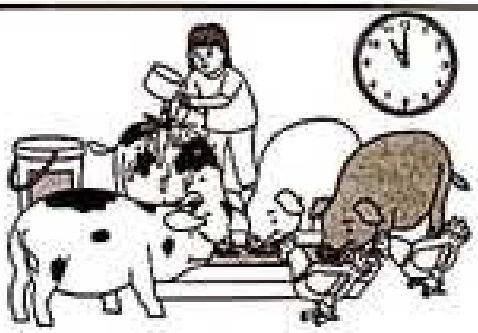

នារីឱ្យ បាយជ្រូក
ម៉ោង១១ថ្ងៃត្រង់

លំហាត់

១. ចូរបំពេញម៉ោងនិងតួសទ្រនិចនាឬិកា

ក

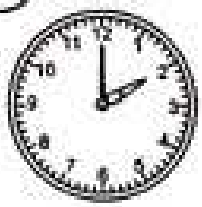

អានថា
ម៉ោង....

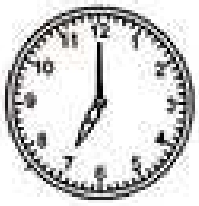

អានថា
ម៉ោង....

ខ

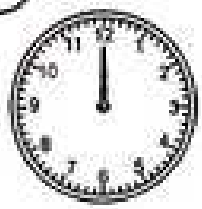

ម៉ោង៤

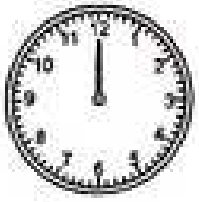

ម៉ោង១០

២. ចូរពិនិត្យរូបភាពរួចត្រាប់ម៉ោង

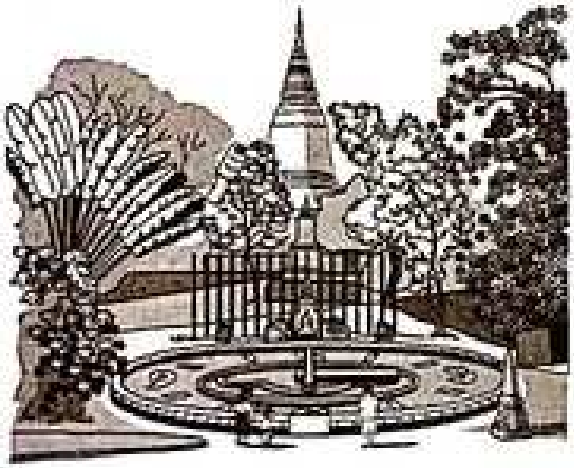

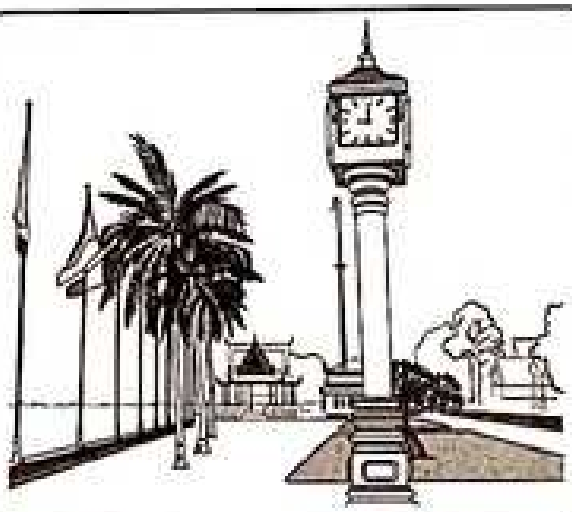

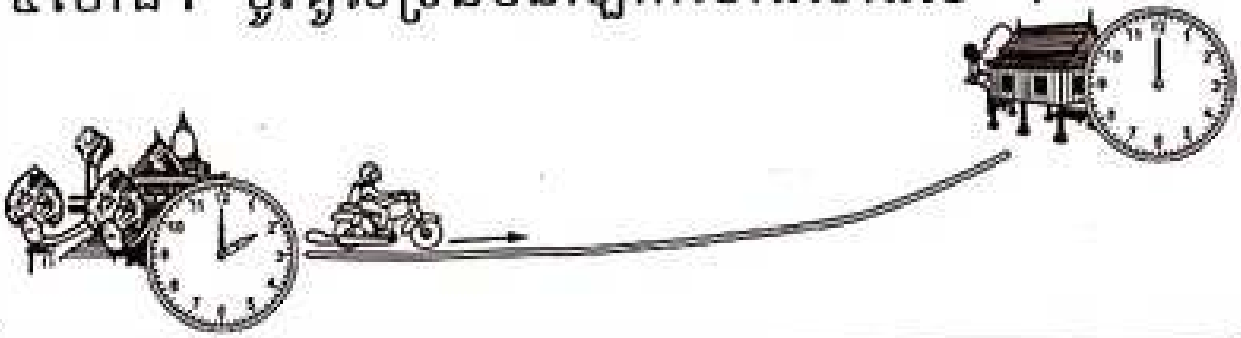

លាងហុងផ្ទៃដំណើរពីភ្នំពេញទៅស្រុកប្រើរយៈពេល
៥ម៉ោង។ ចូរតួសទ្រនិចនាឬិកាម៉ោងទៅផល់ ។

ថ្ងៃក្នុងមួយសប្តាហ៍

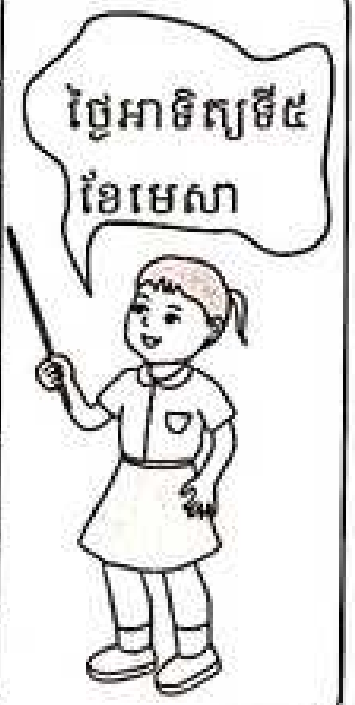

ខែ មេសា ឆ្នាំ ២០១៥						
ចន្ទ	អង្គារ	ពុធ	ព្រហស្បតិ៍	សុក្រ	សៅរ៍	អាទិត្យ
		១	២	៣	៤	៥
៦	៧	៨	៩	១០	១១	១២
១៣	១៤	១៥	១៦	១៧	១៨	១៩
២០	២១	២២	២៣	២៤	២៥	២៦
២៧	២៨	២៩	៣០			

ខែក្នុងមួយឆ្នាំ

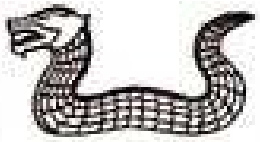 ១. មករា	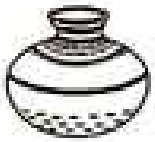 ២. កុម្ភៈ	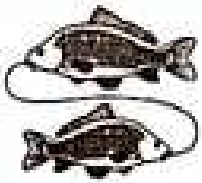 ៣. មីនា	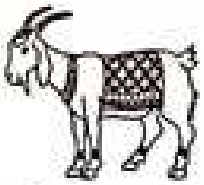 ៤. មេសា
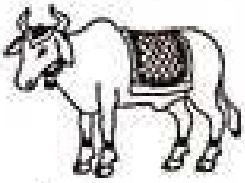 ៥. ឧសភា	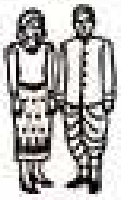 ៦. មិថុនា	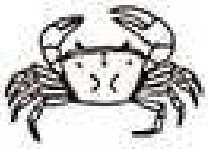 ៧. កក្កដា	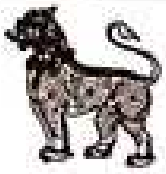 ៨. សីហា
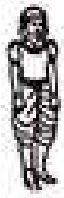 ៩. កញ្ញា	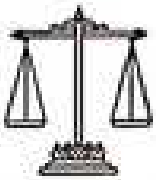 ១០. តុលា	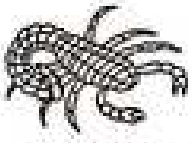 ១១. វិច្ឆិកា	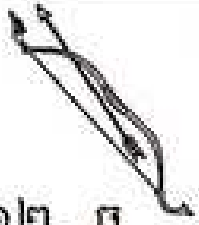 ១២. ធ្នូ

លំហាត់

១. ចូរមើលប្រតិទិនរួចផ្ទៀងសំណួរខាងក្រោម

ខែ មករា ឆ្នាំ ២០១៥					
អាទិត្យ		៤	១១	១៨	២៥
ចន្ទ		៥	១២	១៩	២៦
អង្គារ		៦	១៣	២០	២៧
ពុធ		៧	១៤	២១	២៨
ព្រហស្បតិ៍	១	៨	១៥	២២	២៩
សុក្រ	២	៩	១៦	២៣	៣០
សៅរ៍	៣	១០	១៧	២៤	៣១

ក. មួយសប្តាហ៍មានប៉ុន្មានថ្ងៃ? ថ្ងៃអ្វីខ្លះ?

ខ. ថ្ងៃទី ៧ ខែមករាជាថ្ងៃអ្វី?

គ. តើខែមករាមានប៉ុន្មានថ្ងៃ?

ឃ. តើខែនេះថ្ងៃសុក្រមានប៉ុន្មានថ្ងៃ? ថ្ងៃទីប៉ុន្មានខ្លះ?

ង. ថ្ងៃទីមួយនៃសប្តាហ៍ជាថ្ងៃអ្វី?

ច. ថ្ងៃទី ៣១ ខែមករាជាថ្ងៃអ្វី?

២. ចូរបំពេញឈ្មោះខែក្នុង.....ខាងក្រោមតាមលំដាប់ខែ

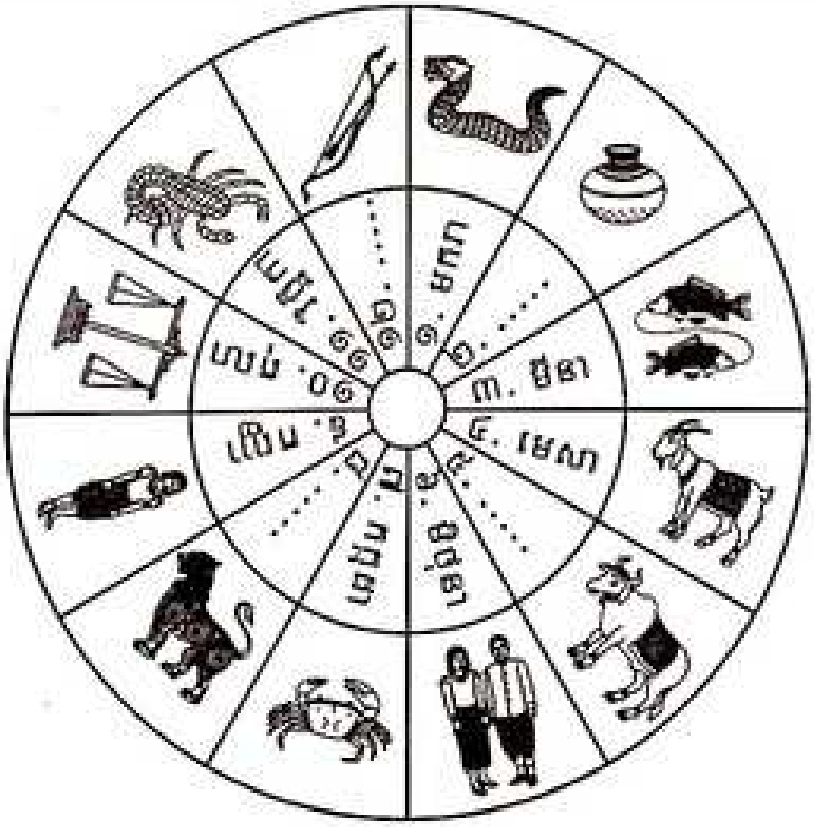

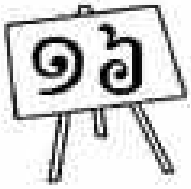

ក្រាបរូបភាព

ការផ្ទុំរូបជាក្រុម

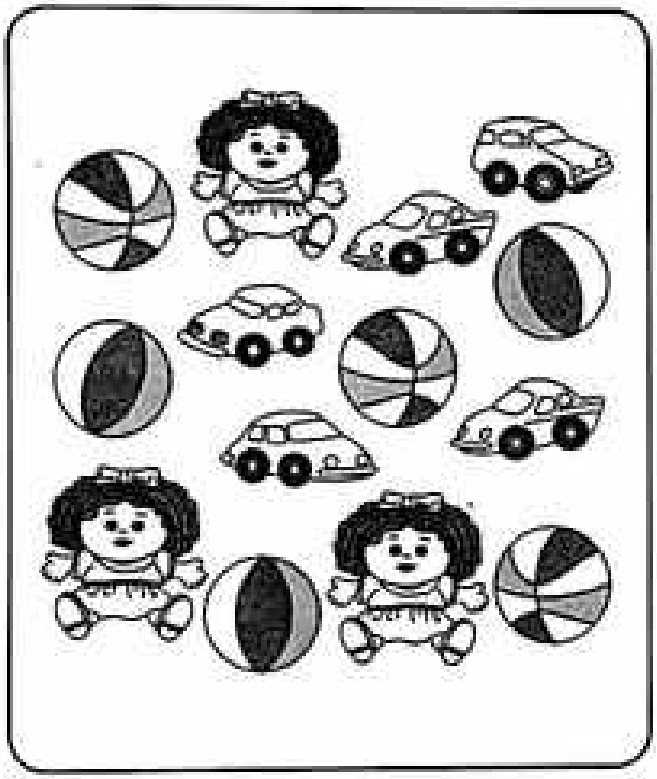

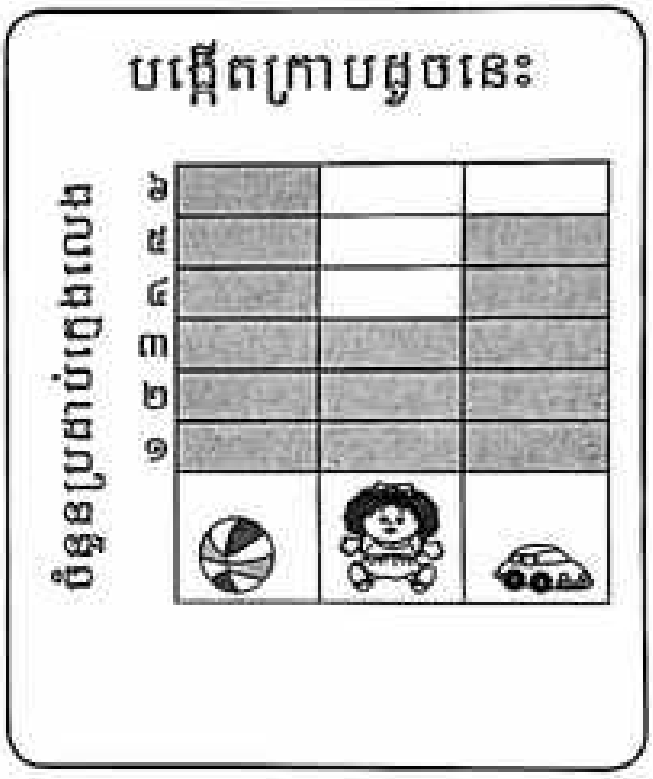

ផ្ទុំរូបប្រដាប់ក្មេងលេងរួចតាងជាក្រាបរូបភាព

តាមក្រាបរូបភាព:

ក. តើ 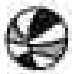 មានប៉ុន្មាន? ៦

ខ. តើ 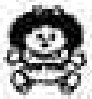 មានប៉ុន្មាន? _____

គ. តើ 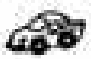 តិចជាង 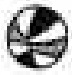 ប៉ុន្មាន? _____

ឃ. តើ 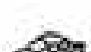 ច្រើនជាង 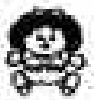 ប៉ុន្មាន? _____

ង. តើប្រដាប់ក្មេងលេងទាំងអស់មានប៉ុន្មាន? _____

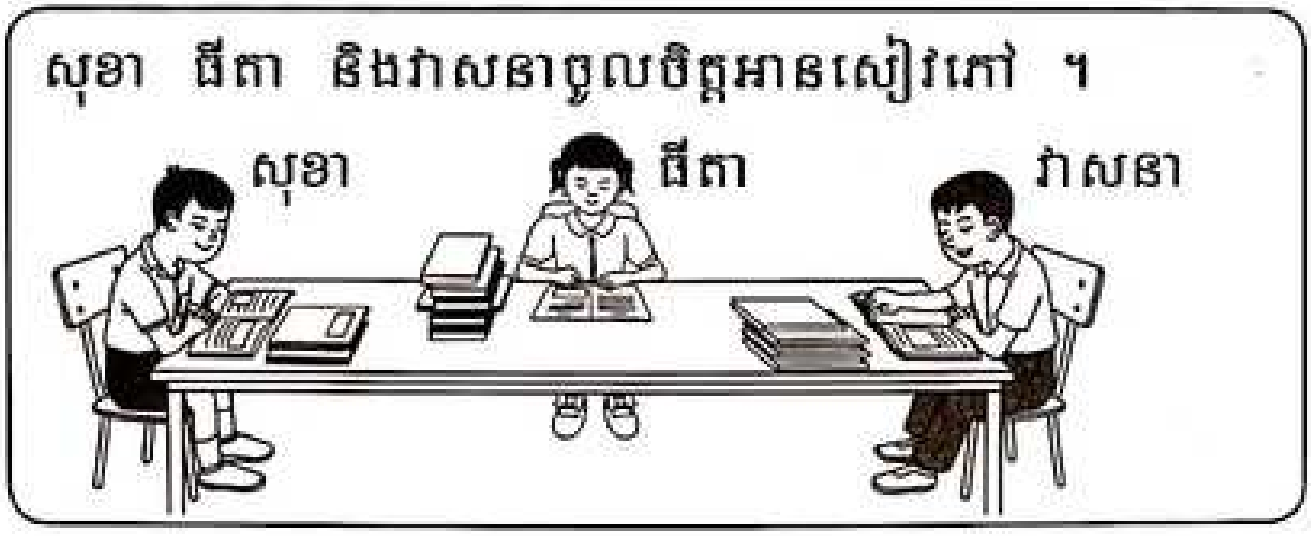

ខាងក្រោមនេះជាក្រាបរូបភាពបង្ហាញពីចំនួនសៀវភៅដែលពួកគេបានអានៅសណ្ឋាគារ ។

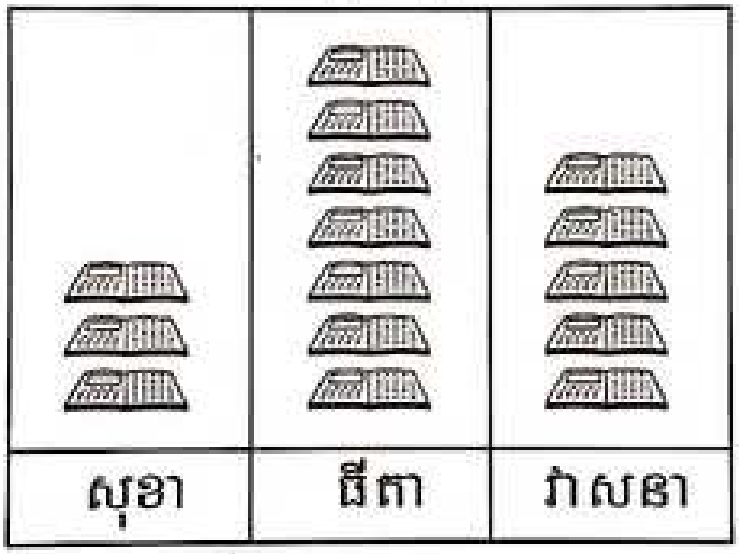

ក. សុខាអានសៀវភៅបានចំនួន ៣ ក្បាល ។
ខ. ធីតាអានសៀវភៅបានចំនួន ៧ ក្បាល ។
គ. វ៉ាសនាអានសៀវភៅបានចំនួន ៥ ក្បាល ។
ឃ. ធីតាអានសៀវភៅបានច្រើនជាងគេ ។
ង. វ៉ាសនាអានសៀវភៅបានច្រើនជាងសុខា ២ ក្បាល ។
ច. ពួកគេទាំងបីនាក់អានសៀវភៅបាន ១៥ ក្បាល ។

លំហាត់

១. ខាងក្រោមជាចំណីអាហារសិស្សចូលចិត្ត

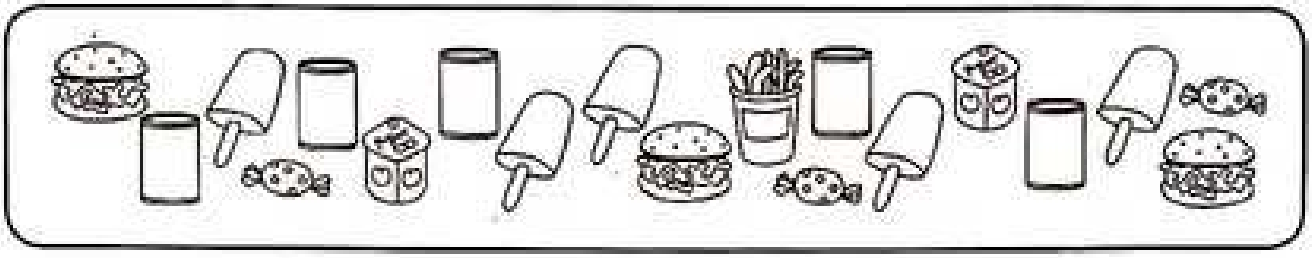

ក. ចូរផាត់ពណ៌ក្នុង ▭ តាងចំនួនចំណីអាហារ

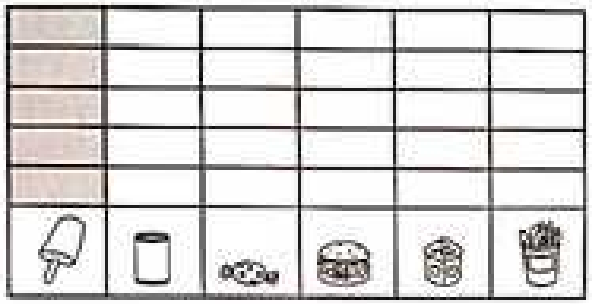

ខ. តើ 🍦 មានចំនួនប៉ុន្មាន?

គ. តើ 🥤 ច្រើនជាង 🍪 ចំនួនប៉ុន្មាន?

២. ខាងក្រោមជាចំនួនសត្វក្នុងសួនមួយ

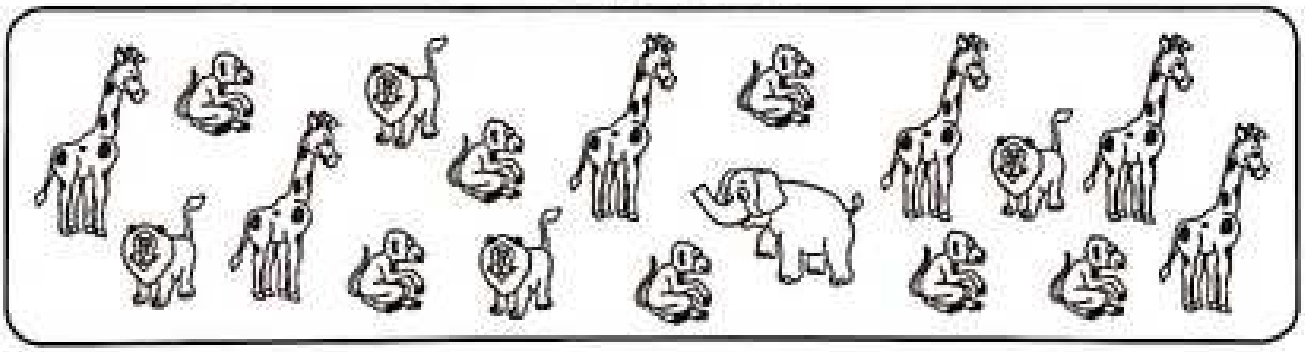

ក. ចូរផាត់ពណ៌ក្នុង ▭ តាងចំនួនសត្វនីមួយៗ

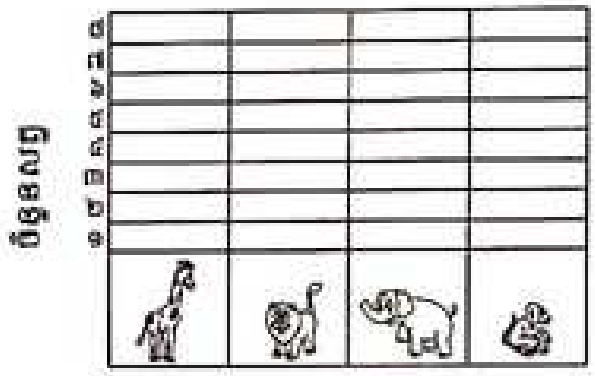

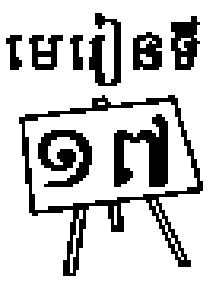

ខ. តើសត្ว 🦒 មានចំនួនប៉ុន្មាន?

គ. តើសត្ว 🦁 ច្រើនជាងសត្ว 🐘 ចំនួនប៉ុន្មាន?

ចំនួននិងតម្លៃ
លេខតាមខ្នង់

ចំនួន ២១ ដល់ ៣០

	ចំនួន	ពាក្យ
	២១	អ្នកមួយ
	២២	អ្នកពីរ
	២៣	អ្នកបី
	២៤	អ្នកបួន
	២៥	អ្នកប្រាំ
	២៦	អ្នកប្រាំមួយ
	២៧	អ្នកប្រាំពីរ
	២៨	អ្នកប្រាំបី
	២៩	អ្នកប្រាំបួន
	៣០	សាមសិប

ចំនួន ៤០ ដល់ ៦០

	ចំនួន	ពាក្យ
	៤០	សែសិប
	៥០	ហាសិប
	៦០	ហុកសិប

	៤៤	សែសិបបួន
	៥៦	ហាសិបប្រាំមួយ
	៦៣	ហុកសិបបី
	៦៧	ហុកសិបប្រាំពីរ

ចំនួន ៦០ ដល់ ១០០

	ចំនួន	ពាក្យ
	៧០	ចិតសិប
	៨០	ប៉ែតសិប
	៩០	កៅសិប
	១០០	មួយរយ

	៦៥	ហុកសិបប្រាំ
	៧៣	ចិតសិបបី
	៨៤	ប៉ែតសិបបួន
	៩៩	កៅសិបប្រាំបួន

១. ចូររាប់ចំនួនតាមរូប

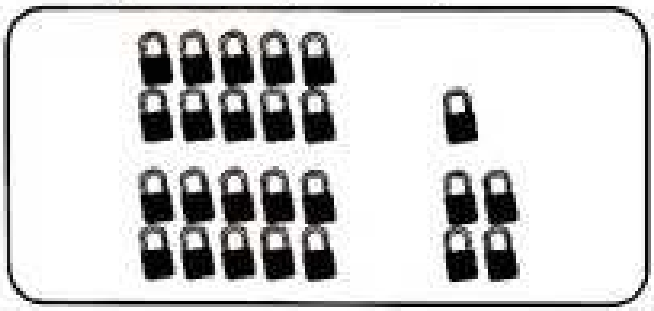

២៣ ២៤ ២៥

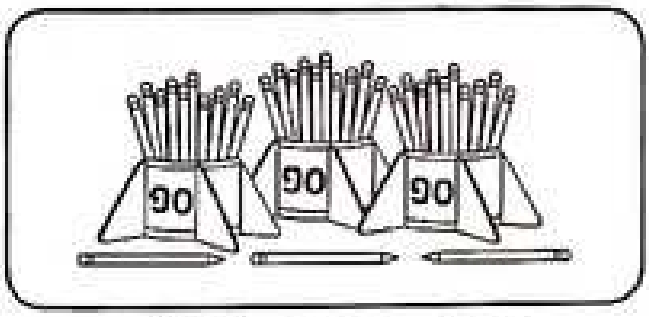

២៨ ៣៣ ៤៣

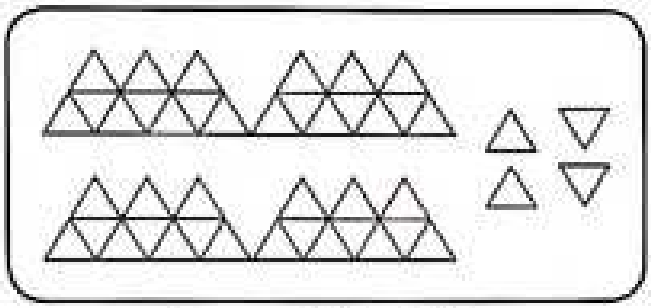

៤៣ ៤៤ ៥៤

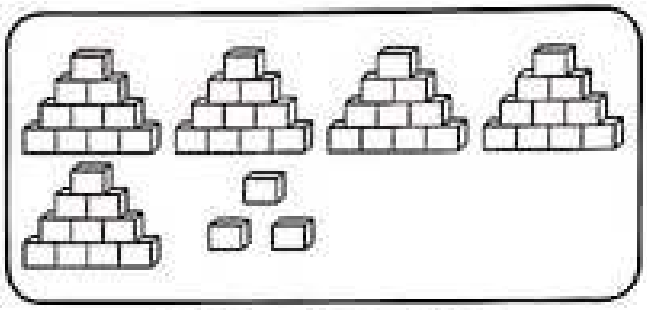

៣៣ ៤៣ ៥៣

២. ចូរសរសេរចំនួនក្នុង □

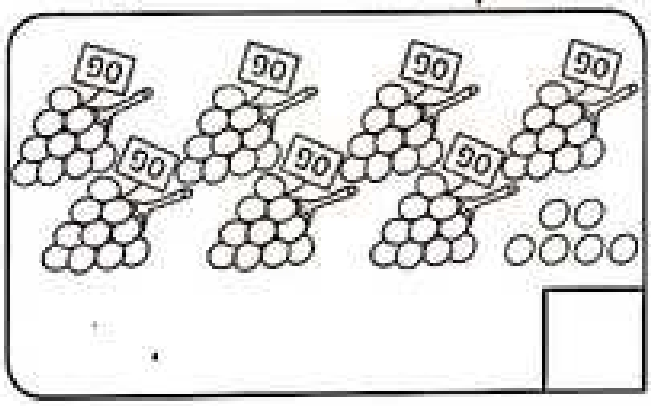

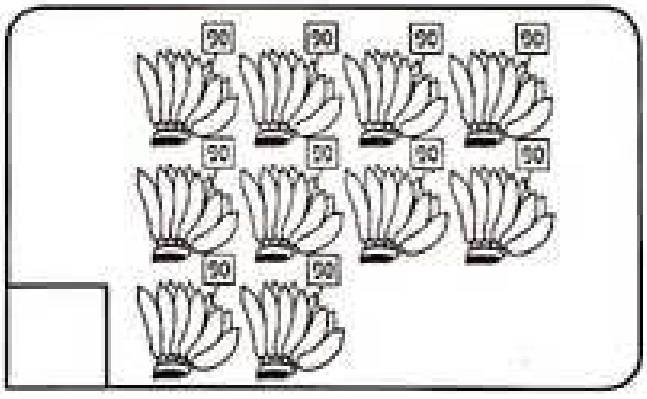

៣. ចូរប្រៀបធៀបចំនួនដោយប្រើសញ្ញា < > និង =

ក. ២៤ □ ៣៥ ខ. ៥៨ □ ៤៨ គ. ៦០ □ ៤៣

ឃ. ៦៧ □ ៦៧ ង. ៧៣ □ ៨៧ ច. ៨៩ □ ៩៩

ខ្ទង់រាយ ខ្ទង់ដប់

ក. ៣៤

ខ្ទង់ដប់	ខ្ទង់រាយ
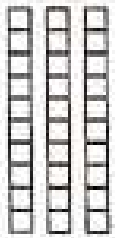	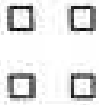
៣	៤

ខ. ៦៧

ខ្ទង់ដប់	ខ្ទង់រាយ
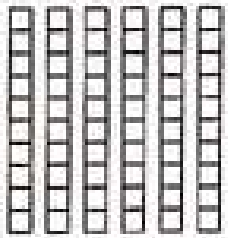	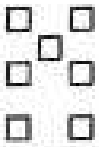
៦	៧

លំហាត់

ចូរបំពេញចំនួនក្នុងតារាងខាងក្រោម

ក. ៥៦

ខ្ទង់ដប់	ខ្ទង់រាយ
៥	៦

ខ. ៨៤

ខ្ទង់ដប់	ខ្ទង់រាយ

គ. ៩៤

ខ្ទង់ដប់	ខ្ទង់រាយ

ឃ. ៧៨

ខ្ទង់ដប់	ខ្ទង់រាយ

ង. ៤៧

ខ្ទង់ដប់	ខ្ទង់រាយ

ច. ៦៩

ខ្ទង់ដប់	ខ្ទង់រាយ

តម្លៃលេខតាមខ្នង់

ខ្នង់ដប់	ខ្នង់ភាយ	សំគាល់
៤	៤	លេខ ៤ នៅខ្នង់ដប់មានតម្លៃ ៤០ លេខ ៤ នៅខ្នង់ភាយមានតម្លៃ ៤
៥	៨	លេខ ៥ នៅខ្នង់ដប់មានតម្លៃ ៥០ លេខ ៨ នៅខ្នង់ភាយមានតម្លៃ ៨
៦	៤	លេខ ៦ នៅខ្នង់ដប់មានតម្លៃ ៦០ លេខ ៤ នៅខ្នង់ភាយមានតម្លៃ ៤
៧	០	លេខ ៧ នៅខ្នង់ដប់មានតម្លៃ ៧០ លេខ ០ នៅខ្នង់ភាយមានតម្លៃ ០

លំហាត់

ចូរសរសេរចំនួនក្នុងតារាងរួចបំពេញចន្លោះ

ក. 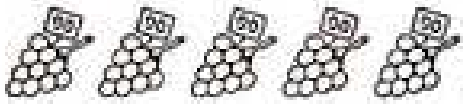 ooooo ..៥៥..

ខ្ទង់ដប់	ខ្ទង់ភាយ
៥	៥

លេខ ៥ នៅខ្ទង់ភាយមានតម្លៃ ..៥..

លេខ ៥ នៅខ្ទង់ដប់មានតម្លៃ ..៥0..

ខ. 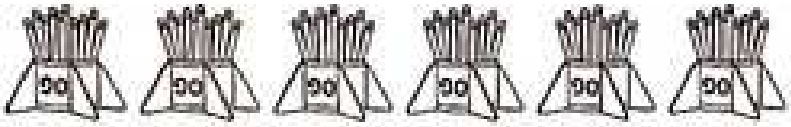 .....

ខ្ទង់ដប់	ខ្ទង់ភាយ

លេខ ០ នៅខ្ទង់ភាយមានតម្លៃ .....

លេខ ៦ នៅខ្ទង់ដប់មានតម្លៃ .....

គ. 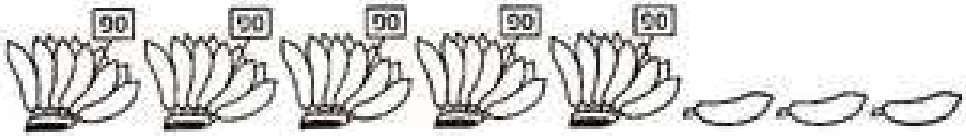 .....

ខ្ទង់ដប់	ខ្ទង់ភាយ

លេខ ៣ នៅខ្ទង់ភាយមានតម្លៃ .....

លេខ ៥ នៅខ្ទង់ដប់មានតម្លៃ .....

ឃ. 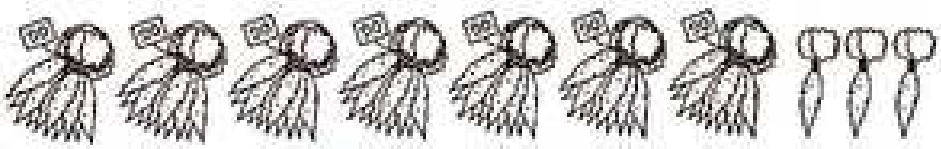 .....

ខ្ទង់ដប់	ខ្ទង់ភាយ

លេខ ៣ នៅខ្ទង់ភាយមានតម្លៃ .....

លេខ ៧ នៅខ្ទង់ដប់មានតម្លៃ .....

លំហាត់សាឡើងវិញ

១. ចូរសរសេរចំនួន

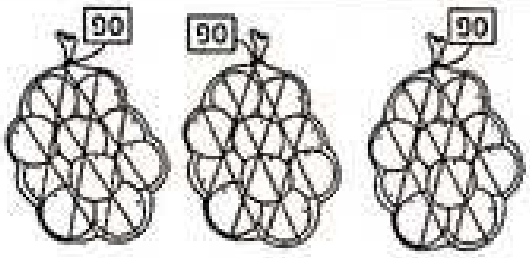

_____

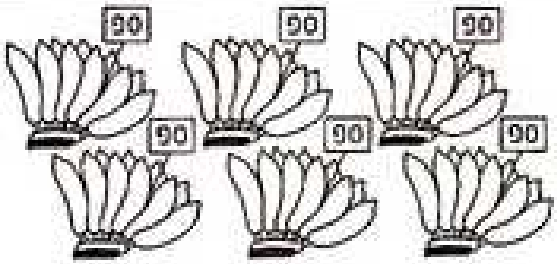

_____

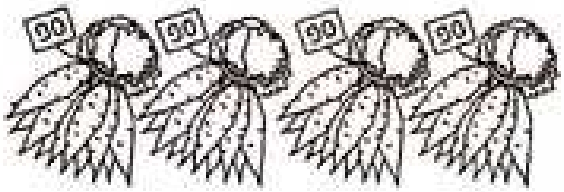

_____

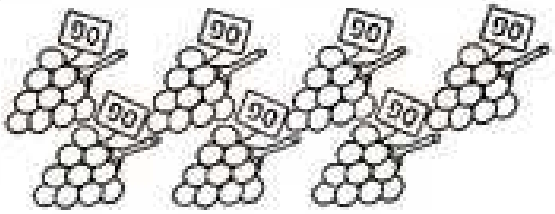

_____

២. ចូរសរសេរចំនួនក្នុងតារាងរួចបំពេញចន្លោះ

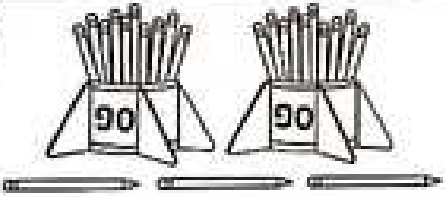

ក

ខ្ទង់ដប់	ខ្ទង់ភាព
២	៣

២៣ .....

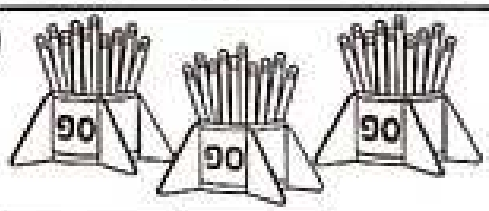

ខ

ខ្ទង់ដប់	ខ្ទង់ភាព

.....

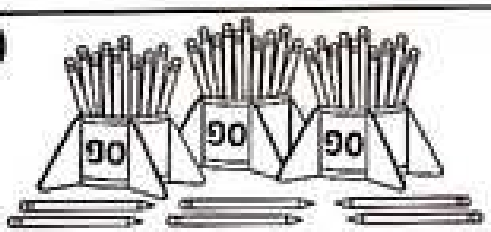

គ

ខ្ទង់ដប់	ខ្ទង់ភាព

.....

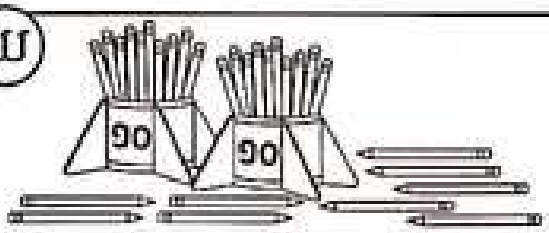

ឃ

ខ្ទង់ដប់	ខ្ទង់ភាព

.....

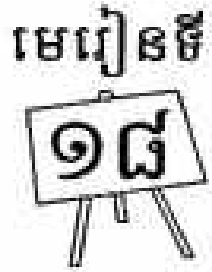

រូបិយវត្ថុ

ប្រភេទក្រដាសប្រាក់រៀល

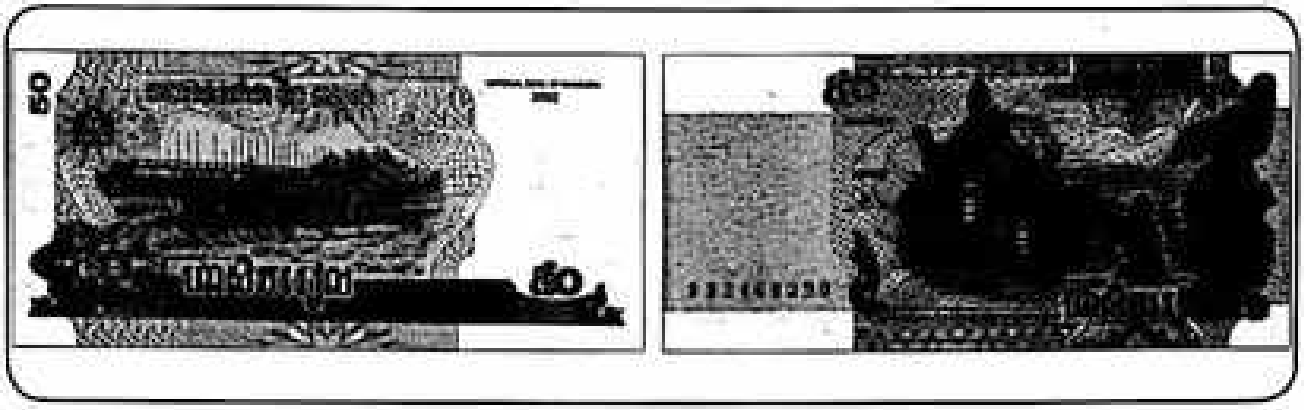

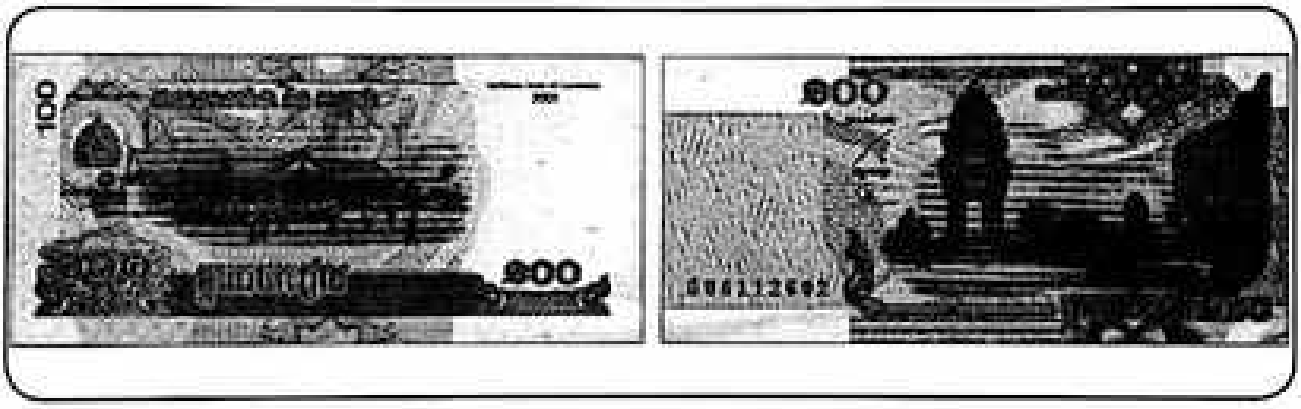

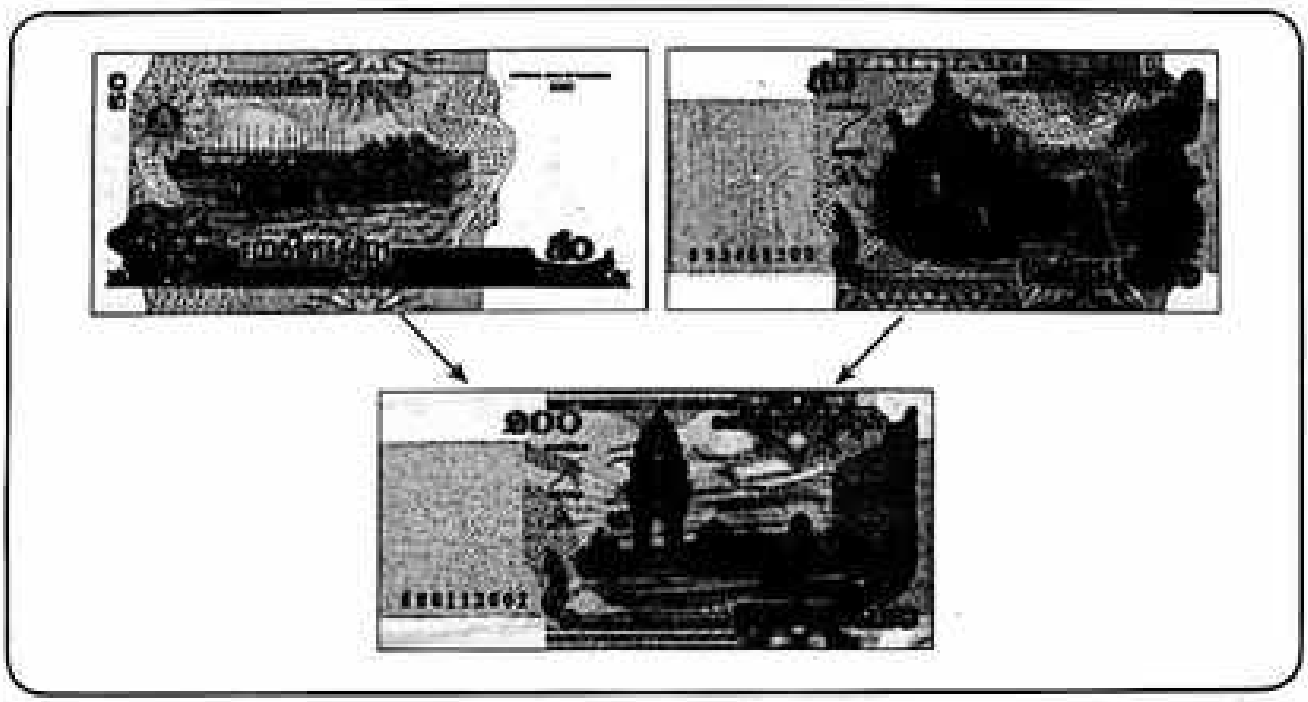

លំហាត់

១. ចូរវង់លើអក្សរតាងក្រដាសប្រាក់

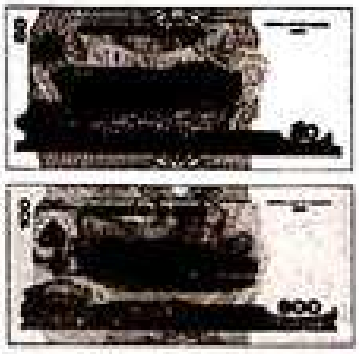

ហាសិបរៀល

ក

ខ

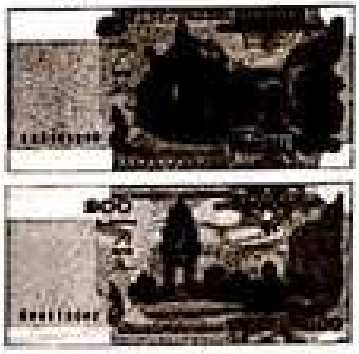

មួយរយរៀល

ក

ខ

២. ចូរវង់វត្ថុណាដែលអាចទិញបាន

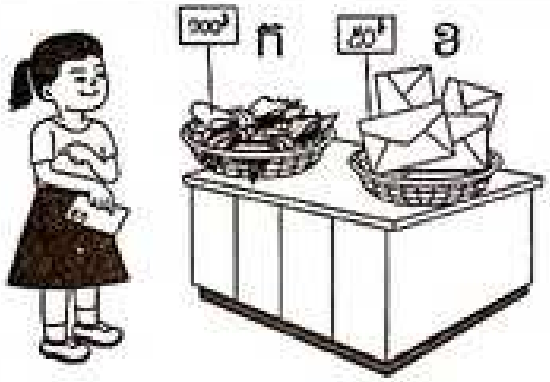

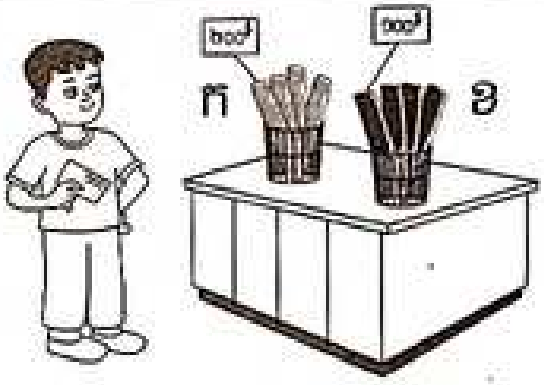

៣.ចំណោទ

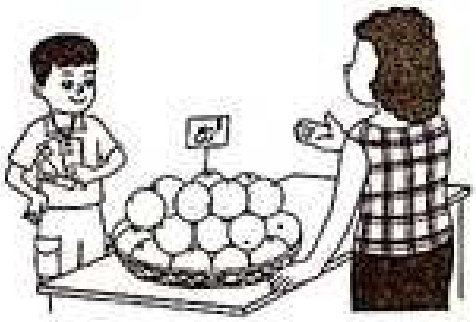

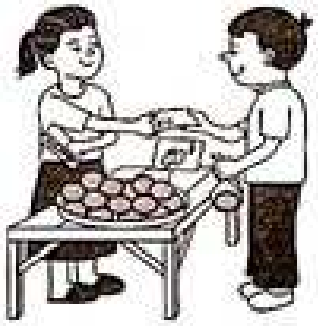

តើសុខទិញក្រូចបានប៉ុន្មាន?

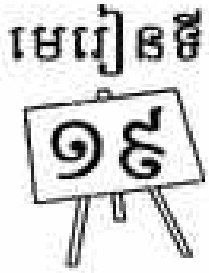

តើនារីត្រូវអាប់លុយឱ្យផលប៉ុន្មាន?

លំនាំគំរូ

លំនាំតាមលេខ

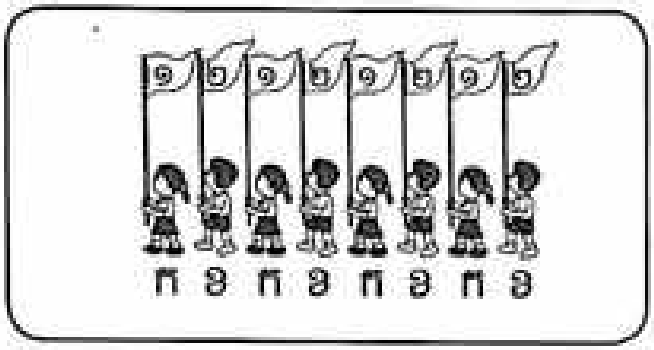

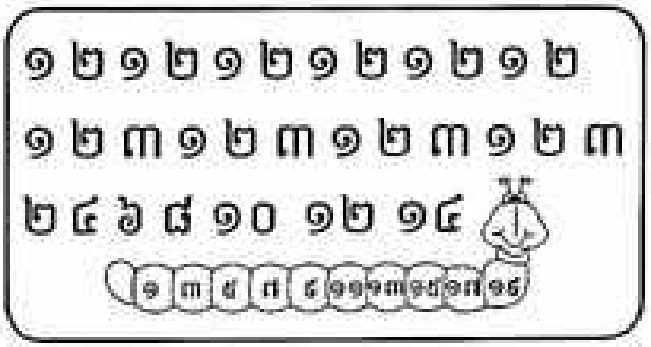

លំនាំតាមរូប

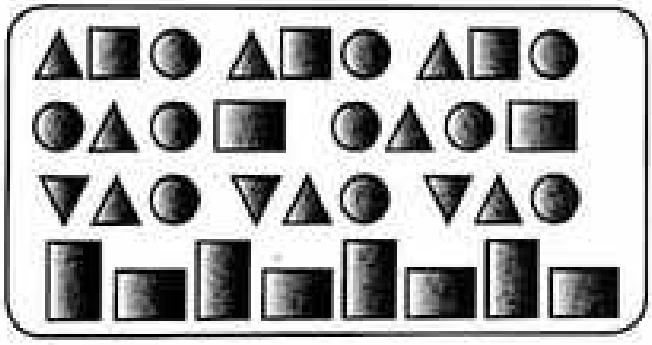

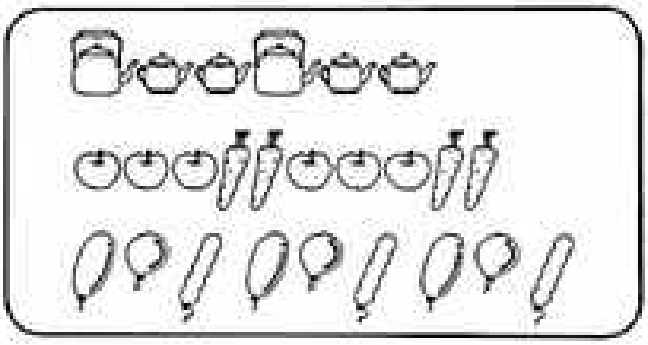

លំនាំតាមលេខស្មុគ

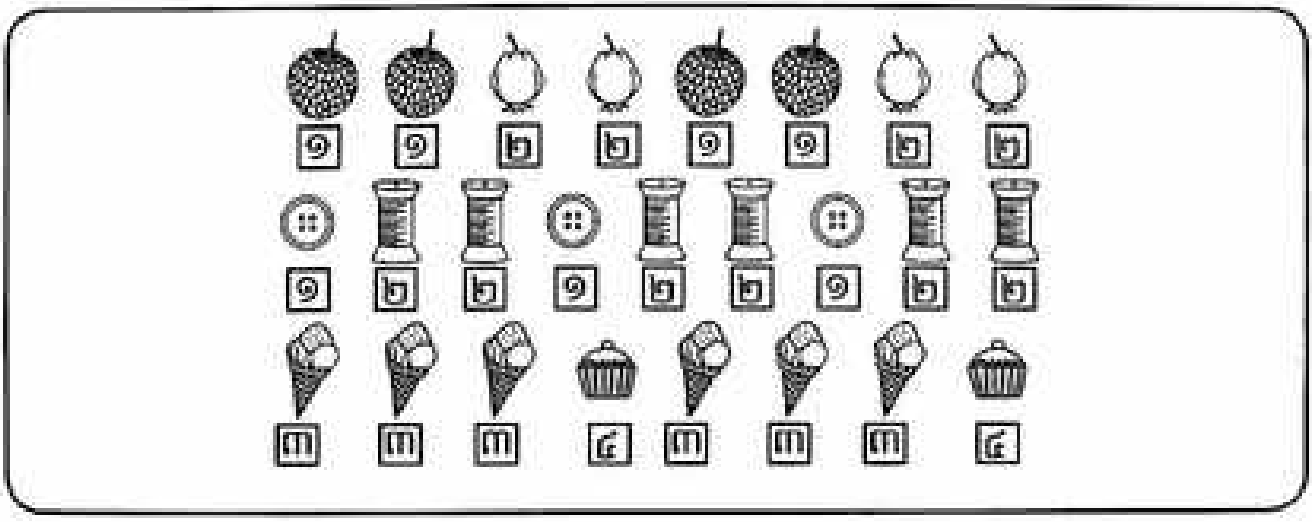

លំហាត់

១. ចូរបំពេញលំនាំគំរូខាងក្រោម:

ក. ១២៣ ; ១២៣ ; ១□□ ; □□□។

ខ. ៣៣៥ ; ៣៣៥ ; ៣□ ៥ ; □៣□។

គ. 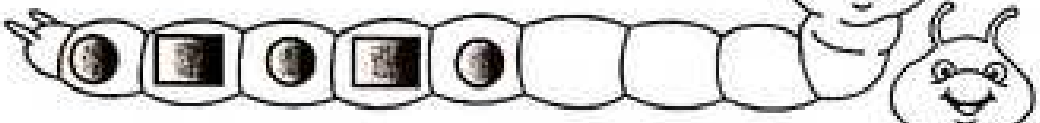

ឃ. 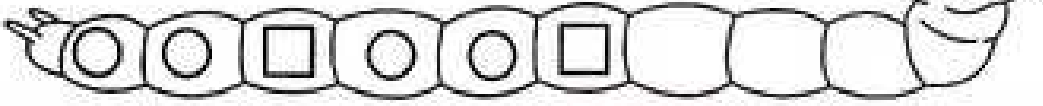

២. ចូរវង់លំនាំគំរូដែលត្រូវ

១. 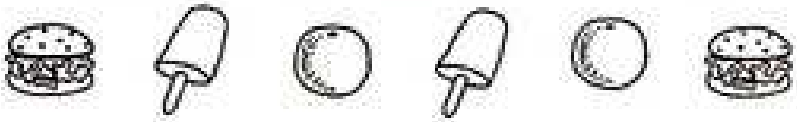

២. 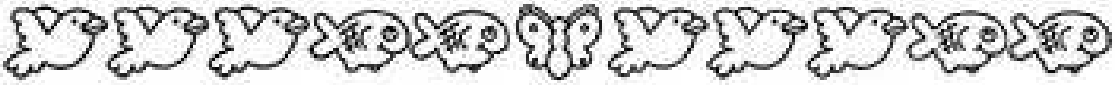

៣. 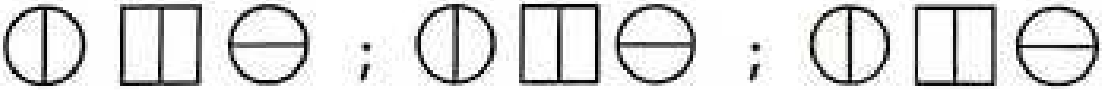

៣. ចូរសរសេរលេខតាមលំនាំគំរូដែលឱ្យ

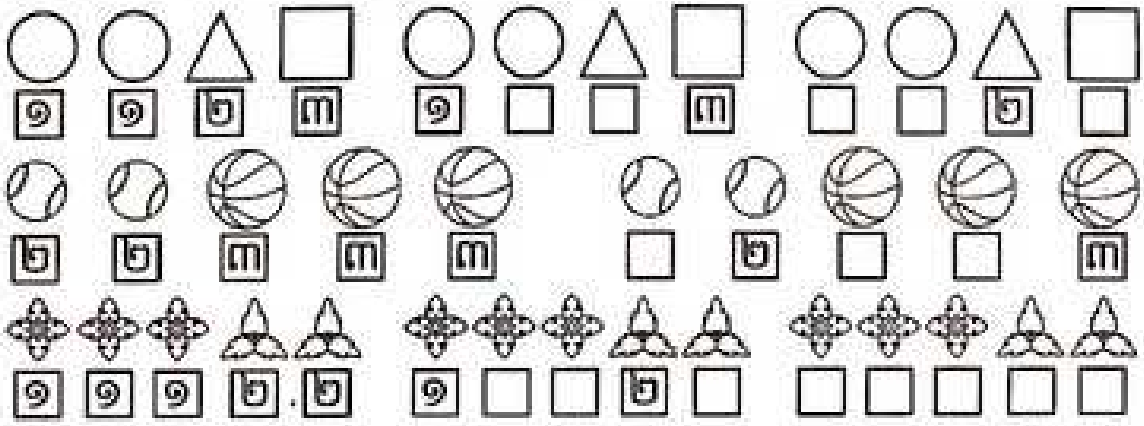