LAB-4
IT-314

Name: Sagar Surati
ID: 202201033

Q.1

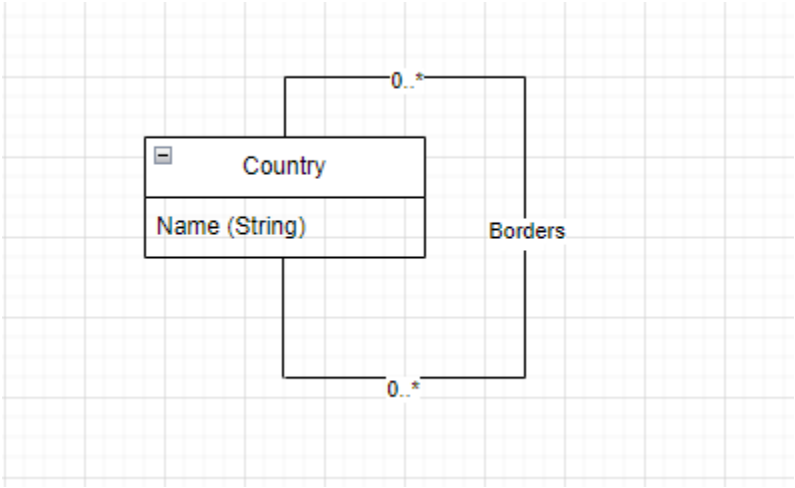

Prepare a class diagram for the following object diagram that shows a portion of Europe.

Q.2

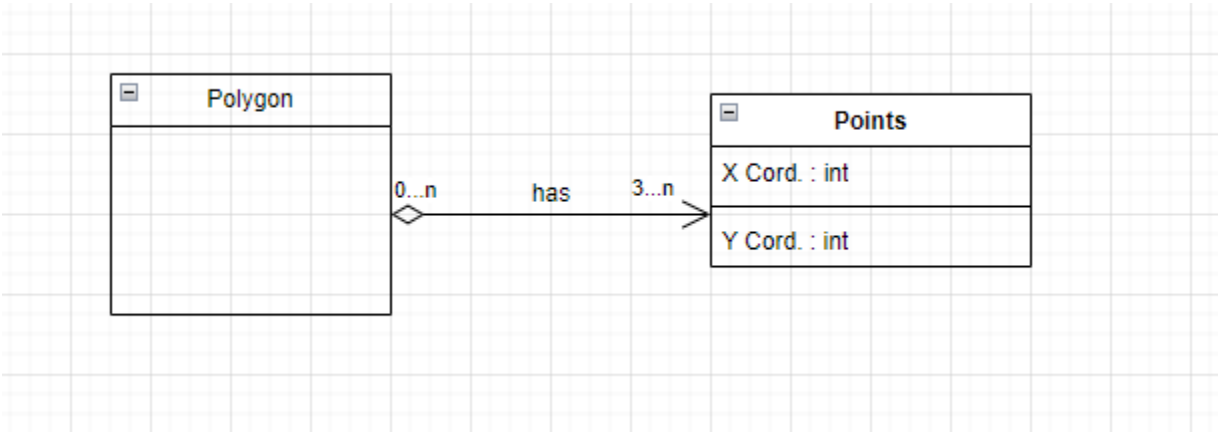

Prepare a class diagram for object diagram given in Figure -2. Explain your multiplicity decisions.

What is the smallest number of points required to construct a polygon? Does it make a difference
whether or not point may be shared between polygons? Your answer should address the fact that
points are ordered.

Q.3

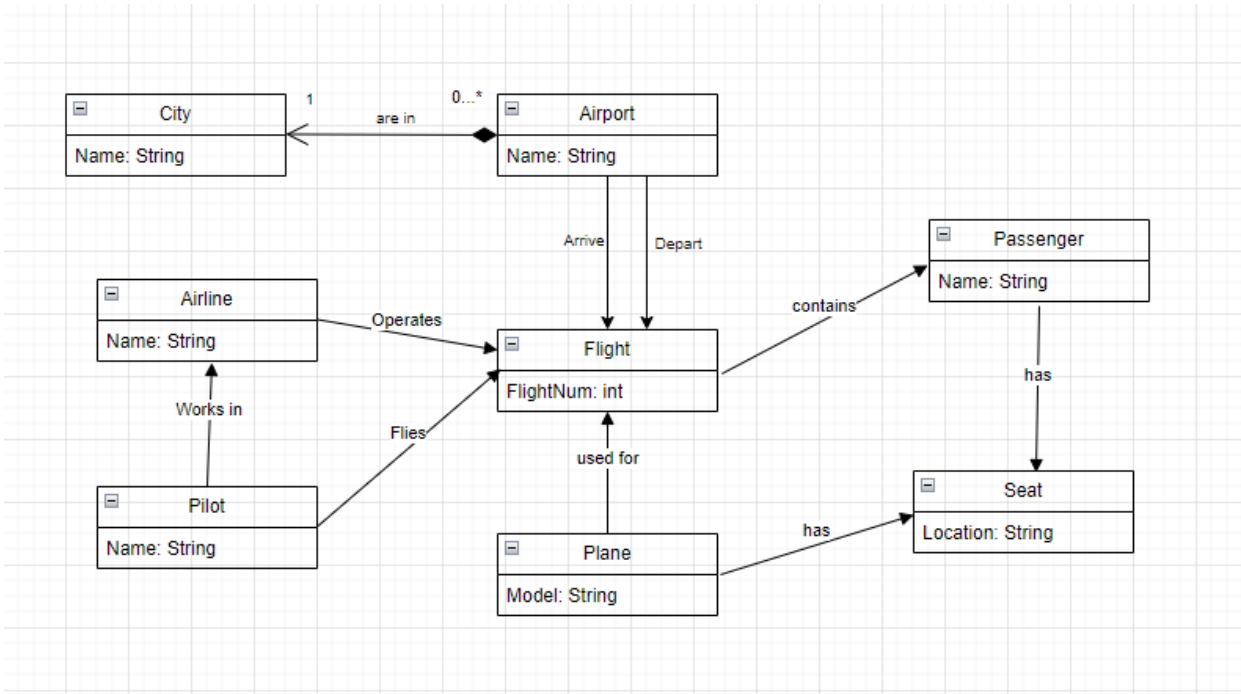

Figure 3 is a partially completed class diagram of an air transportation system. Add multiplicities
in the diagram. Also add association names to unlevelled associations.

Q.4

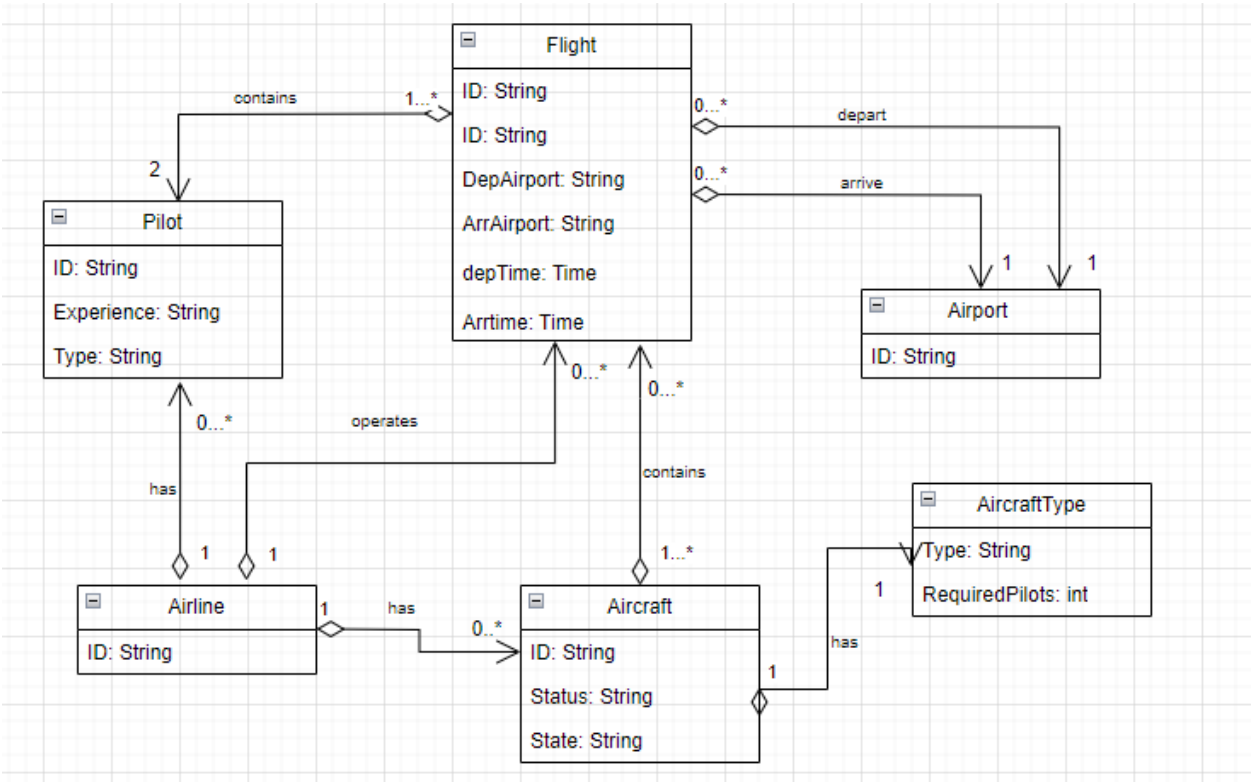

We want to model a system for management of flights and pilots. An airline operates flights. Each
airline has an ID. Each flight has an ID a departure airport and an arrival airport: an airport as a unique
identifier. Each flight has a pilot and a co-pilot, and it uses an aircraft of a certain type; a flight has also
a departure time and an arrival time. An airline owns a set of aircrafts of different types. An aircraft
can be in a working state or it can be under repair. In a particular moment an aircraft can be landed
or airborne. A company has a set of pilots: each pilot has an experience level: 1 is minimum, 3 is
maximum. A type of aeroplane may need a particular number of pilots, with a different role (e.g.:

captain, co-pilot, navigator): there must be at least one captain and one co-pilot, and a captain must
have a level 3.