Assignment 2: Logistic Regression

Introduction

In this assignment, you will implement logistic regression and apply it to two different datasets. Before starting on the programming assignment, go through the lectures for the associated topics.

1. Logistic Regression

In this part of the exercise, you will build a logistic regression model to predict whether a student gets admitted into a university.

Suppose that you are the administrator of a university department and you want to determine each applicant's chance of admission based on their results on two exams. You have historical data from previous applicants that you can use as a training set for logistic regression. For each training example, you have the applicant's scores on two exams and the admissions decision.

Your task is to build a classification model that estimates an applicant's probability of admission based the scores from those two exams.

1.1 Visualizing the Data

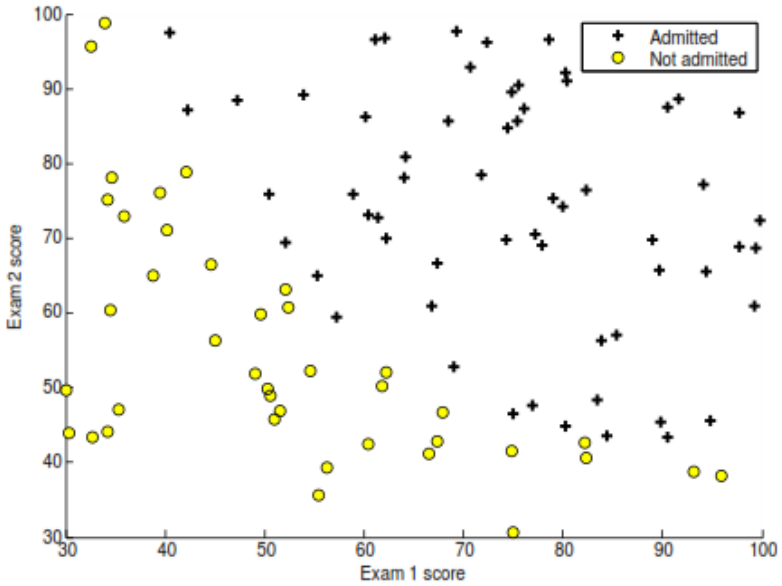

Figure 1: Scatter plot of training data

Before starting to implement any algorithm, it is always good to visualize the data if possible. Write a code to display a figure like Figure 1, where the axes are the two exam scores, and the positive and negative examples are shown with different markers.

1.2 Implementation

1.2.1 sigmoid function

Before you start with the actual cost function, recall that the logistic regression hypothesis is defined as:

$$h_\theta(x) = g(\theta^T x),$$

where function g is the sigmoid function. The sigmoid function is defined as:

$$g(z) = \frac{1}{1+e^{-z}}.$$

Implement the sigmoid function. Your code should also work with Matrices and vectors. For a matrix, your function should perform the sigmoid function on every element.

1.2.2 Cost function and gradient

Now you will implement the cost function and gradient for logistic regression.

Recall that the cost function in logistic regression is

$$J(\theta) = \frac{1}{m}\sum_{i=1}^{m}\left[-y^{(i)}\log(h_\theta(x^{(i)})) - (1-y^{(i)})\log(1-h_\theta(x^{(i)}))\right],$$

and the gradient of the cost is a vector of the same length as θ where the jth element (for $j = 0, 1, \ldots, n$) is defined as follows:

$$\frac{\partial J(\theta)}{\partial \theta_j} = \frac{1}{m}\sum_{i=1}^{m}(h_\theta(x^{(i)}) - y^{(i)})x_j^{(i)}$$

Note that while this gradient looks identical to the linear regression gradient, the formula is actually different because linear and logistic regression have different definitions of $h_\theta(x)$.

1.2.3 Learning Parameters and plotting

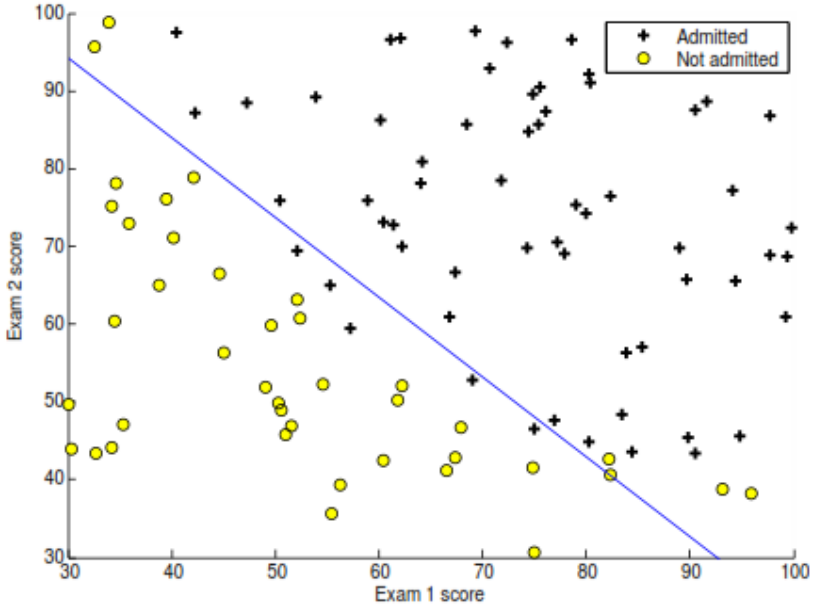

Figure 2: Training data with decision boundary

Implement the gradient descent and find optimal parameters. On optimal parameters you should see the cost is about 0.203. Use final theta value to plot the decision boundary on the training data, resulting in a figure similar to Figure 2.

1.2.4 Evaluating logistic regression

After learning the parameters, you can use the model to predict whether a particular student will be admitted. For a student with an Exam 1 score of 45 and an Exam 2 score of 85, you should expect to see an admission probability of 0.776.

2 Regularized logistic regression

In this part of the exercise, you will implement regularized logistic regression to predict whether microchips from a fabrication plant passes quality assurance (QA). During QA, each microchip goes through various tests to ensure it is functioning correctly.

Suppose you are the product manager of the factory and you have the test results for some microchips on two different tests. From these two tests, you would like to determine whether the microchips should be accepted or rejected. To help you make the decision, you have a dataset of test results on past microchips, from which you can build a logistic regression model.

2.1 Visualizing the data

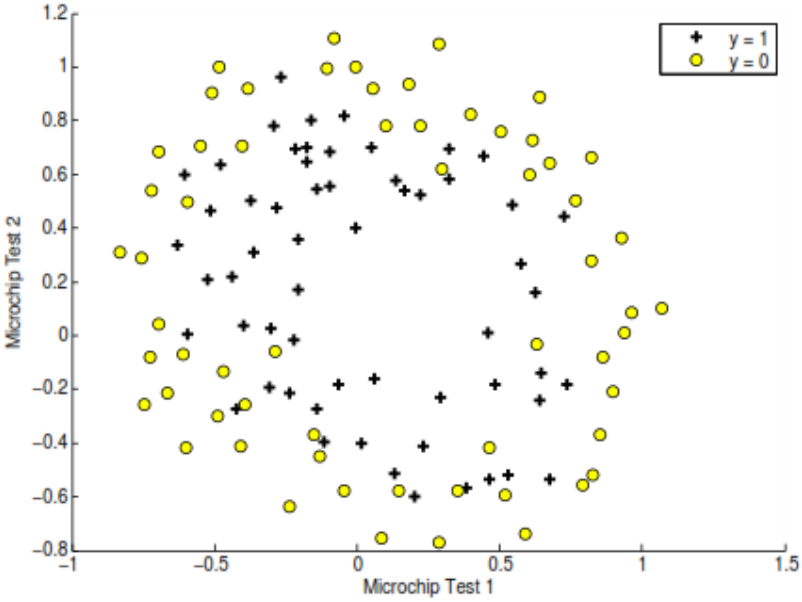

Figure 3: Plot of training data

For the logistic regression task, write the code to plot a
figure like Figure 3, where the axes are the two test scores, and the positive ($y = 1$, accepted) and negative ($y = 0$, rejected) examples are shown with different markers.

Figure 3 shows that our dataset cannot be separated into positive and negative examples by a straight-line through the plot. Therefore, a straightforward application of logistic regression will not perform well on this dataset since logistic regression will only be able to find a linear decision boundary.

2.2 Feature mapping

One way to fit the data better is to create more features from each data point. In the next parts of the exercise, you will map the features into all polynomial terms of x_1 and x_2 up to the sixth power.

$$\text{mapFeature}(x) = \begin{bmatrix} 1 \\ x_1 \\ x_2 \\ x_1^2 \\ x_1 x_2 \\ x_2^2 \\ x_1^3 \\ \vdots \\ x_1 x_2^5 \\ x_2^6 \end{bmatrix}$$

As a result of this mapping, our vector of two features (the scores on two QA tests) has been transformed into a 28-dimensional vector. A logistic regression classifier trained on this higher-dimension feature vector will have a more complex decision boundary and will appear nonlinear when drawn in our 2-dimensional plot.

While the feature mapping allows us to build a more expressive classifier, it also more susceptible to overfitting. In the next parts of the exercise, you will implement regularized logistic regression to fit the data and also see for yourself how regularization can help combat the overfitting problem.

2.3 Cost function and gradient

Now you will implement code to compute the cost function and gradient for regularized logistic regression.

Recall that the regularized cost function in logistic regression is

$$J(\theta) = \frac{1}{m}\sum_{i=1}^{m}\left[-y^{(i)}\log(h_\theta(x^{(i)})) - (1-y^{(i)})\log(1-h_\theta(x^{(i)}))\right] + \frac{\lambda}{2m}\sum_{j=1}^{n}\theta_j^2.$$

With initial values of thetas (initialized to all zeros), you should see that the cost is about 0.693.

2.3.1 Learning Parameters and Plotting

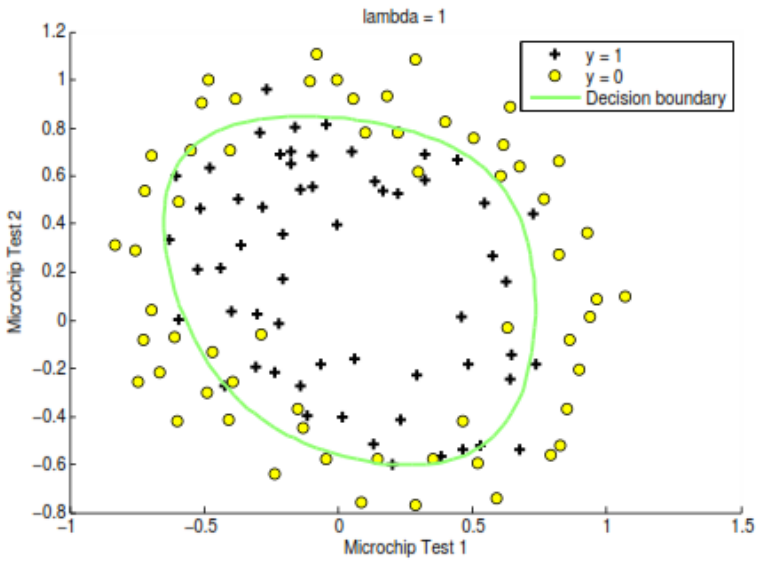

Figure 4: Training data with decision boundary ($\lambda = 1$)

Implement the gradient descent and find optimal parameters. Use final theta value to plot the decision boundary on the training data, resulting in a figure similar to Figure 4.

2.3.2 Try Different Regularization Parameters:

In this part of the exercise, you will get to try out different regularization parameters for the dataset to understand how regularization prevents overfitting.

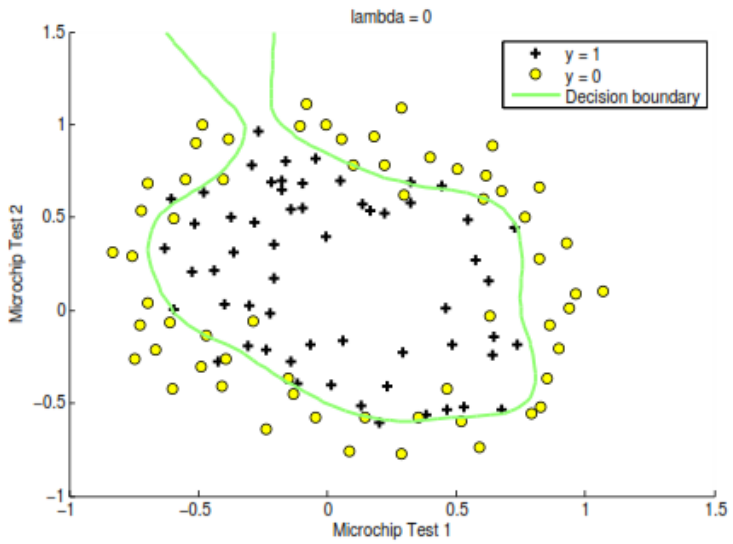

Figure 5: No regularization (Overfitting) ($\lambda = 0$)

Notice the changes in the decision boundary as you vary λ. With a small λ, you should find that the classifier gets almost every training example correct, but draws a very complicated boundary, thus overfitting the data (Figure 5). This is not a good decision boundary: for example, it predicts that a point at $x = (-0.25, 1.5)$ is accepted ($y = 1$), which seems to be an incorrect decision given the training set.

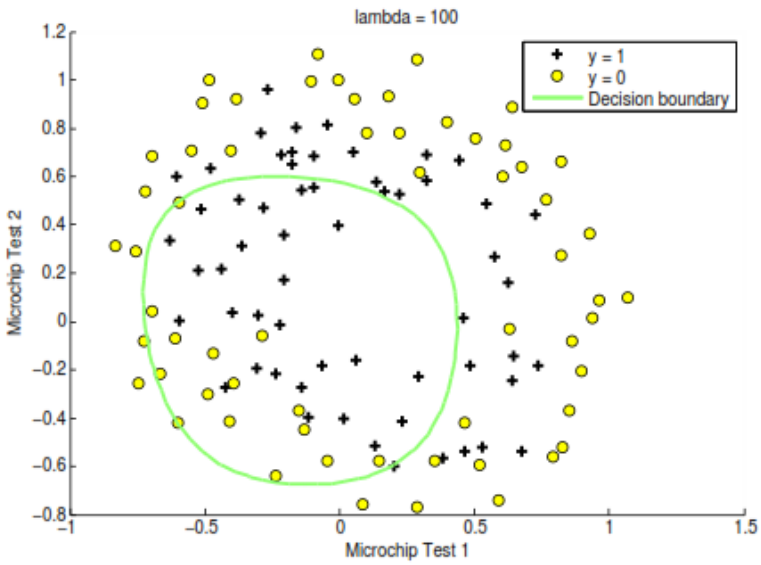

Figure 6: Too much regularization (Underfitting) ($\lambda = 100$)

With a larger λ, you should see a plot that shows an simpler decision boundary which still separates the positives and negatives fairly well. However, if λ is set to too high a value, you will not get a good fit and the decision boundary will not follow the data so well, thus underfitting the data (Figure 6).