Name _____ Date _____

Finding Area Using Square Units

Find the area of each figure. A quick hint is to rearrange the composition of each figure to make it a shape you can work with.

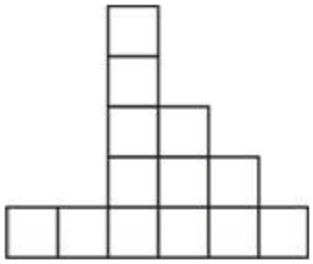

1. Area = ____

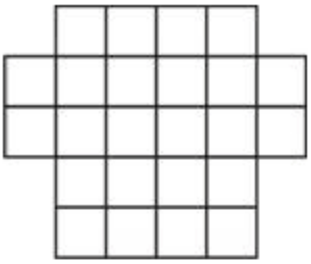

2. Area = ____

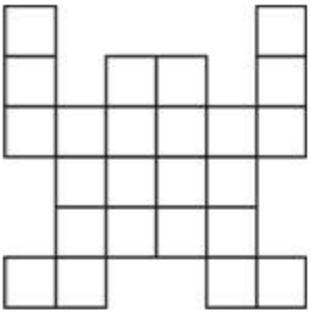

3. Area = ____

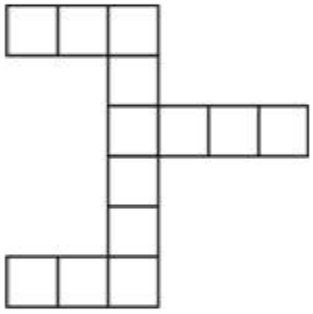

4. Area = ____

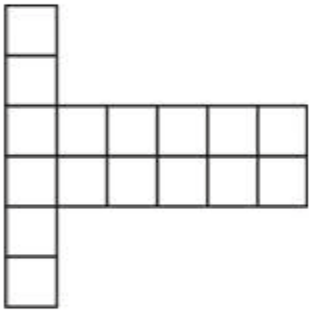

5. Area = ____

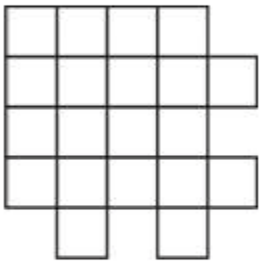

6. Area = ____

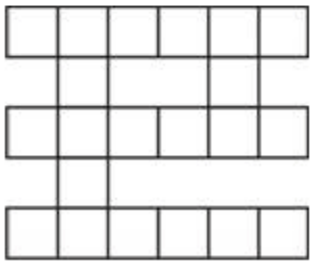

7. Area = ____

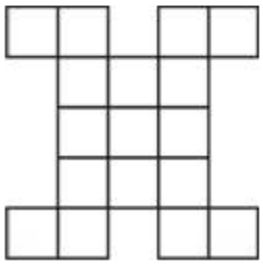

8. Area = ____

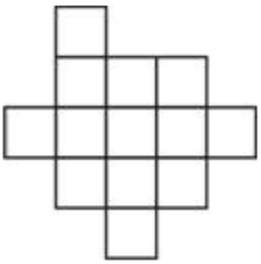

9. Area = ____

©This area and/or perimeter worksheet is from www.teach-nology.com