P.7 RESOURCE MOCK SPONSORED BY

ST. FRANCIS BORGIA MUKONO

SPECIAL SET 3

SST

Time Allowed: 2 Hours 15 Minutes

Random No.							Personal No.		

CANDIDATE'S NAME .....

CANDIDATE'S SIGNATURE.....

DISTRICT NAME.....

Read the following instructions carefully:

1.This paper has **two** sections: **A** and **B.**

2.Section**A** has **40** questions (**40 marks**)

3.Section **B** has **15** questions (**6 marks**)

4.Answer **all** questions . all answers to both sections **A** and **B must** be written in the spaces provided.

5.**All** answers must be written using a **blue** or **black ball** point **pen** or **ink**. Diagrams should be drawn in a pencil.

6.**Unnecessary** changes in your work may lead to **loss** of marks.

7.Any handwriting that **cannot** be easily read may lead to **loss** of marks.

8.**Do not** fill anything in the table indicated: **FOR EXAMINERS' USE ONLY** and boxes inside the question paper.

ONLY		
Qn. No	MARKS	EXR'S No.
1 – 10		
11 – 20		
21 – 30		
31 – 40		
41 – 43		
44 – 46		
47 – 49		
50 – 52		
53 – 55		
TOTAL		

CamScanner

SECTION A: (40 MARKS)

1. What is the capital of Uganda's neighbour in the north?

_____

2. In which way is rainfall important to farmers?

_____

3.

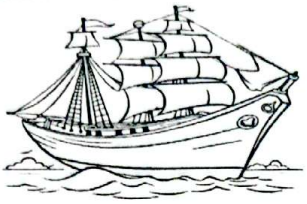

Which group of foreigners used the means of transport below to come to the East African coast?

_____

4. Why does government encourage couples to use family planning methods?

_____

5.

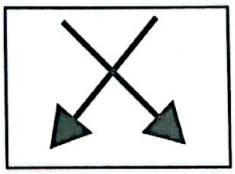

Name the map symbol below.

_____

6. Why do some rift valley lakes have salty water?

_____

7. Why should Ugandans pay taxes promptly?

_____

8. Why did the Kikuyu hate the white settlers during the colonial?era

_____

9. State any **one** characteristic of Equinox.

_____

10. Give **one** way the people of East Africa benefited from the coming of missionaries

_____

11. Give **one** reason why most game parks are found in areas with savanna grasslands.

_____

12. Why is Tabora and Zanzibar towns remembered in the history of slave trade in East Africa?

_____

13. Mention any **one** traditional method of preserving fish used in East Africa.

_____

14. State any one danger caused by lack of money among people.

_____

15. Give a reason why the Bantu migrated from their homeland.

_____

CamScanner

16. State **one** reason why the British used indirect rule in Uganda.

17. State **one** piece of information collected during national population and housing census in Uganda.

18. Give **one** way in which culture is being practiced in our communities.

19. How did early man benefit from the discovery of fire?

20. In which way do people benefit from industries in their areas?

21. How is the problem of water shortage being solved in Karamoja sub-region.

22. How did the Acholi oppose the British policy of forced gun registration?

23. Give **one** reason for the formation of the East African Community (EAC) in 1967?

24. State **one** way of managing waste in our environment.

25. In which **one** way does the Electoral Commission organize elections in Uganda?

26. State any **one** danger that can result from staying in a community without laws.

27. Name any **one** kingdom that was formed after the decline of Bunyoro-Kitara Empire in East Africa.

28. State **one** way the fixing of boundaries affected the people of East Africa.

29. Mention any **one** product got from crude oil used by vehicles.

30. Write any **one** way a person can become a citizen of Uganda.

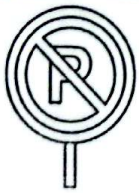

31. What does the road sign represent?

32. Give one way farmers in the dry areas of East Africa help their crops to grow well.

CamScanner

33. Write one example of basic needs.

34. Give one reason why a map should have a compass direction.

35. How is a shopkeeper helpful in a community?

For questions 36 – 40, answer Either the Christianity or the Islamic question but not both on the same number.

36. **Either:** Why did Jesus perform miracles?

Or: Why did Prophet Isa perform miracles?

37. **Either:** Write **one** thing used during baptism.

Or: Why do Muslims perform ablution?

38. **Either:** Give **one** way Abraham showed faith to God.

Or: Give **one** way Prophet Ibrahim showed faith to Allah.

39. **Either:** Which angel announced the birth of Jesus to Mary?

Or: Which angel brought the first revelation of the Quran to Prophet Muhammad?

40. **Either:** State any **one** factor considered before choosing a good marriage partner.

Or: State any **one** factor considered before choosing a good marriage partner.

SECTION B: 60 MARKS

41. a) State any **one** cause of population growth.

b) Name any **two** natural disasters that check population growth.

i)

ii)

c) Give any one way the government of Uganda can control rapid population growth in the country.

CamScanner

42. Match leaders in **List A** to the way how they come into leadership in **List B.**

List A (Leaders)	List B (How they acquire leadership)
Civic leaders	through ordination
Cultural leaders	through elections
Religious leaders	through appointments.
Political leaders	through inheritance.

a) Civic leaders _____
b) Cultural leaders _____
c) Religious leaders _____
d) Political leaders _____

43. a) Which type of budget encourages development?

_____

b) Mention the **two** parts of a budget.
i)_____ ii) _____
c) Why does the government of Uganda make a national budget?

_____

44. a) Name the major tourist attraction in the places below.
i) Lake Nakuru _____
ii) Tsavo National Park _____
b) State **one** challenge facing the tourism industry in East Africa.

_____

c) Give **one** way the above challenge can be solved.

_____

45.

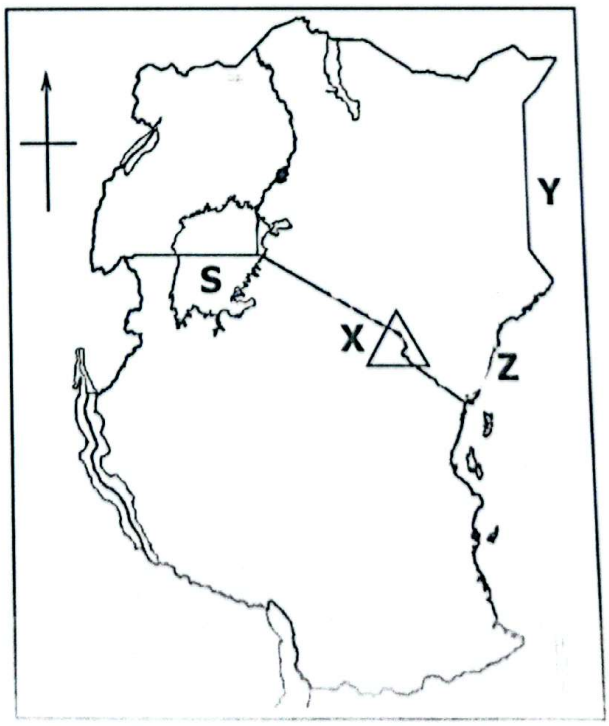

Study the map of East Africa below and use it to answer questions that follow.

CamScanner

a) Name the seaport marked **Z**.

_____

b) How was mountain marked **X** formed?

_____

c) Which explorer circumnavigated lake marked **S**?

_____

d) Name the country marked **Y**.

_____

46. a) Which political party led the following countries to independence:

i) Tanganyika? _____

ii) Uganda? _____

b) Mention **two** ways how people in East Africa demanded for independence from colonialists.

i) _____

ii) _____

47. a) Why were the Portuguese interested in settling at the coast of East Africa?

_____

b) Give **two** reasons why the Portuguese built Fort Jesus at the coast of East Africa.

i) _____

ii) _____

c) State **one** factor that made the Portuguese rule to decline at the coast of East Africa.

_____

48. a) Give any **two** ways people use post office in our community.

i) _____

ii) _____

b) State **one** problem faced while using telephones as a means of communication.

_____

c) How do traders benefit from television and radio stations?

_____

49. a) What does each of the following represent on the Uganda flag:

i) Red colour? _____

ii) Yellow colour? _____

b) Name any **one** document where the Uganda coat of arms is designed.

_____

c) Why do you sing the Uganda anthem at the school assemblies?

_____

50. a) Give any economic activity that can be best done in areas with tropical rainforests of East Africa?

_____

CamScanner

b) State any **one** problem natural forests are facing in Uganda.

_____

c) State any **one** role NEMA plays in Uganda.

_____

d) Give **one** way of caring for vegetation in our areas.

_____

For questions 51 – 55, answer Either the Christianity or the Islamic question but not both on the same number.

51. Either: a) Give any **one** factor that can cause separation between a husband and wife.

_____

b) What does the Bible teach about marriage?

_____

_____

c) Give any **one** reason why some adults fear to marry.

_____

d) Why is marriage called a social activity?

_____

OR : a) Give any **one** factor that can cause separation between a husband and wife.

_____

b) What does the Quran teach about marriage?

_____

c) Give any **one** reason why some adults fear to marry.

_____

d) Why is marriage called a social activity?

_____

52. Either: a) State any **two** reasons why a Christian should work.

i) _____

ii) _____

c) Mention any **one** problem Christians face as they do work.

_____

d) Give any **one** example of work Christians can do to serve God.

_____

OR: a) State any **two** reasons why a Muslim should work.

i) _____

ii) _____

c) Mention any **one** problem Muslims face as they do work.

_____

d) Give any **one** example of work Muslims can do to serve Allah.

_____

CamScanner

53. **Either:** a) When does lent end according to Christianity?

b) Mention **one** eventthat took place on Easter Sunday.

c) Write **one** unusual thing that happened when Jesus was crucified.

d) Why did God send Jesus on earth?

OR: a) When does Saum end in Islam?

b) Mention **one** way Muslims prepare for the end of Saum.

c) Write **one** event of Miraj.

d) Why did Prophet Muhammad perform Miraj?

54. Either: a) Why is a Bible called a Holy book in Christianity?

b) Which book talks about the story of Creation in the Bible?

c) State **two** reasons why Christians read the Bible.

i) _____

ii) _____

OR: a) Why is a Qur'an called a Holy book in Islam?

b) To which prophet was the Qur'an revealed in Islam?

c) State is the beginning Surah in the Qur'an.

d) State **one** way a Muslim can use the Qur'an in his daily life.

55. FOR BOTH

a) State the meaning of the term "suffering".

b) Mention any **two** causes of suffering among God's people today.

i) _____

ii) _____

c) Write down any one type of suffering in our community today.

CamScanner