Assignment 1

Mr Shishir Badave

1 Problem 1

Show that the points$\mathbf{A} = \begin{pmatrix}1\\2\end{pmatrix}, \mathbf{B} = \begin{pmatrix}5\\4\end{pmatrix}, \mathbf{C} = \begin{pmatrix}3\\8\end{pmatrix}, \mathbf{C} = \begin{pmatrix}-1\\-6\end{pmatrix}$

2 Solution

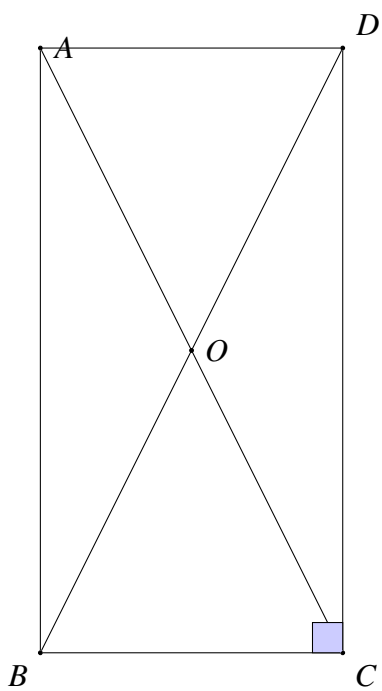

The calculated value of AB, BC, CD and DA is equal to $2\sqrt{5}$ i.e AB=BC=CD=DA Also when we calculate the distance between two digonals AC and BD, It comes $2\sqrt{5}$ i.e AC=BD

So, here we can see distance between all sides and diagonals are equal.

A,B,C and D are the vertices of a square.

□

Answer Image

3 Problem 2

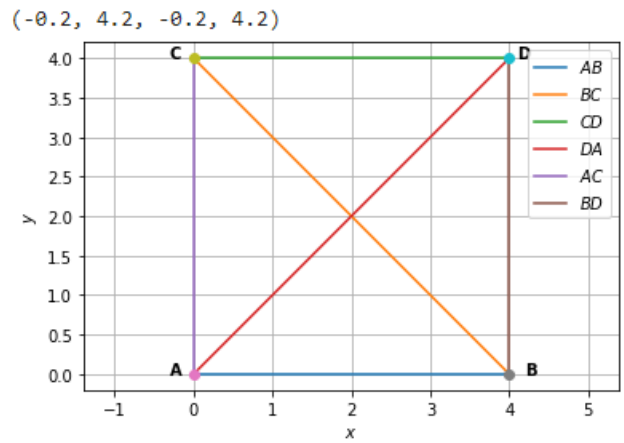

Fig. 0: Answer Image for Q1

Find the coordinates of the point equidistant from three given points$\mathbf{A} = \begin{pmatrix}5\\1\end{pmatrix}, \mathbf{B} = \begin{pmatrix}-3\\-7\end{pmatrix}, \mathbf{C} = \begin{pmatrix}7\\-1\end{pmatrix}$

4 Solution

Applying the distance formula,

if points are equidistant then the length is same

$P(p,q)\equiv(x1,y1)$ and $A(5,1)\equiv(x2,y2)$

$1 \equiv coordinate$P,$2 \equiv coordinate$Q

4.0.0P (P,Q)= (1,2)

The co ordinates were found at points (1,2), The same were plotted on the graph for the representation.

The same is represented as follows-

X- coordinate value 1 Y- coordinate value 2

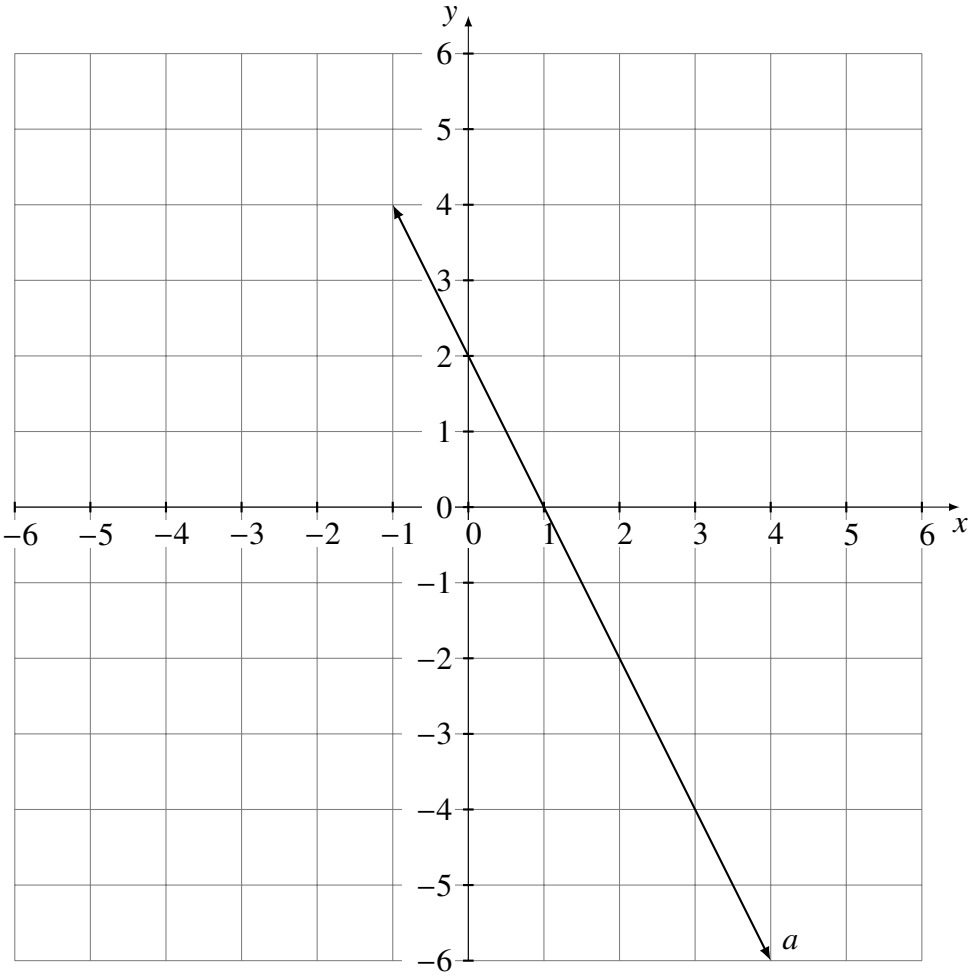

Graphical Output

Thank you!!!