Making a Graph with Frank!

Turning our jellybean measurements into a picture

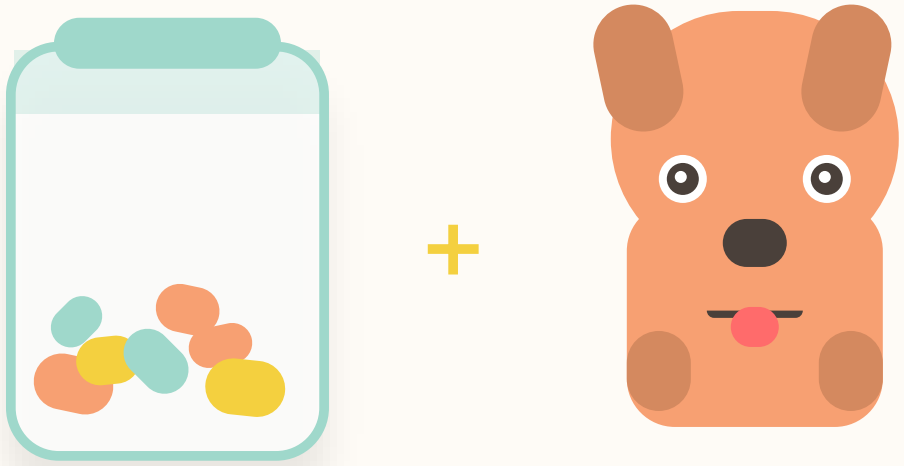

1 What did we measure?

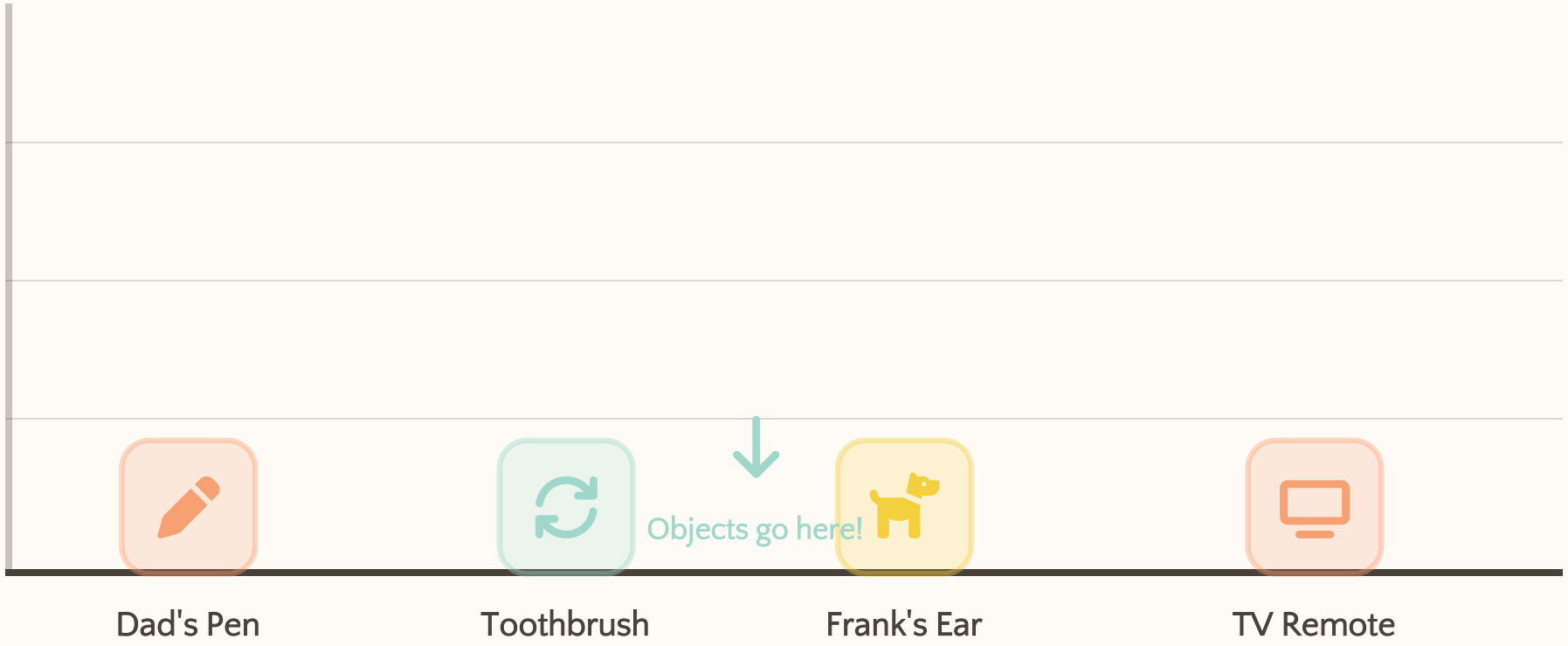

1

The bottom line of the graph is for the objects we are measuring.

X-Axis (Bottom Line)

Remember: The X-axis is where we put the things we measured!

2 How many jellybeans?

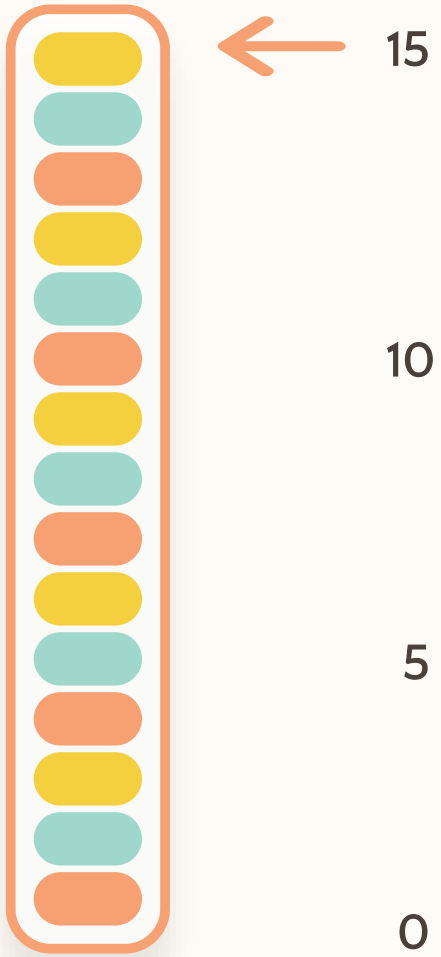

The side line has numbers. It tells us how long things are in jellybeans!

Y-Axis (Side Line)

Numbers go here

The side line shows how many jellybeans tall things are.

Jellybean ruler

Each jellybean = 1 unit of measurement!

Counting up

Start at 0 and count higher as you go up!

We count up: 0, 5, 10, 15...

3 Draw the Bars!

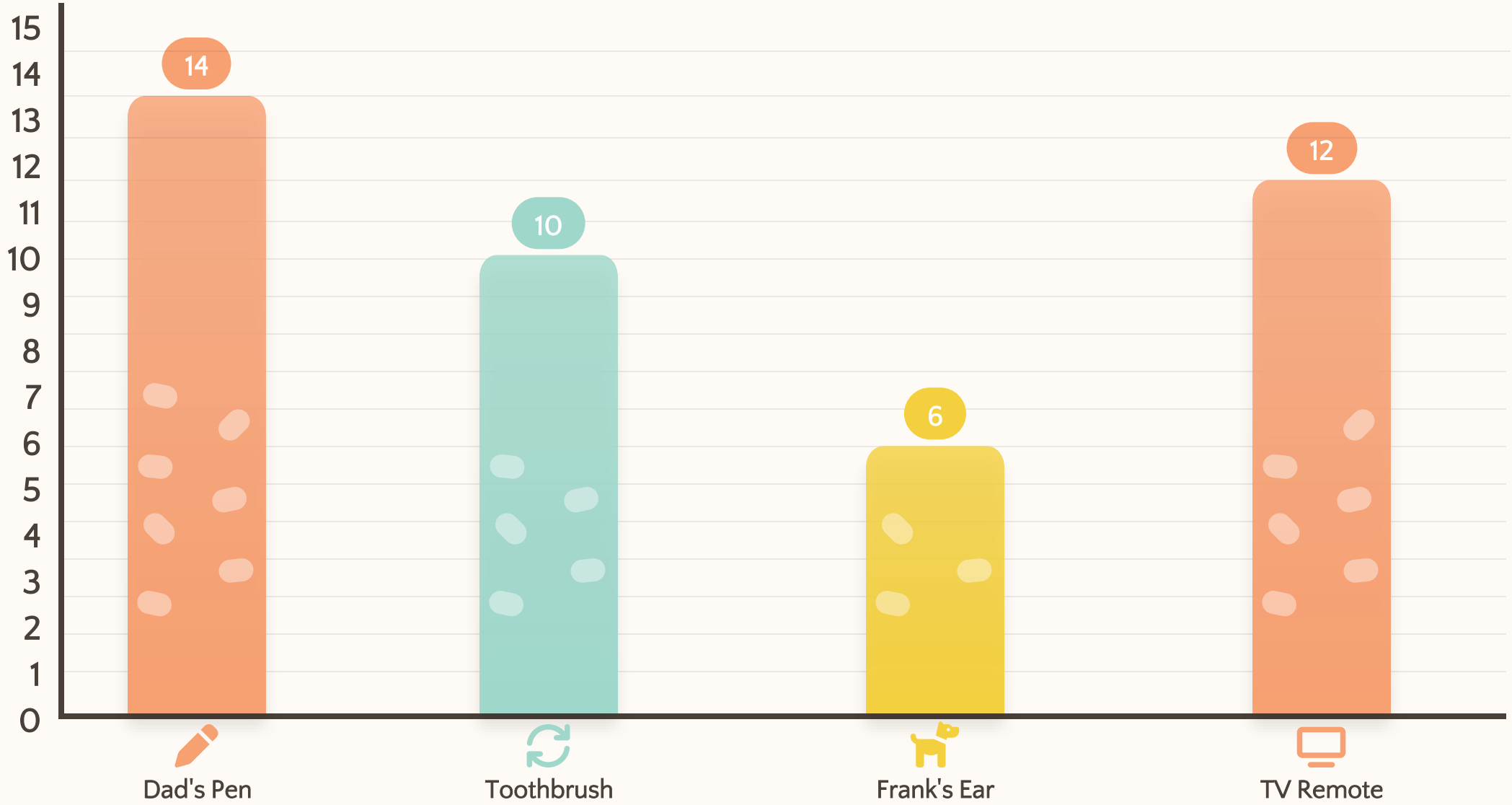

We colour up to the number. Let's make our graph!