CLASS 1 SAMPLE PAPER 1

SECTION-01 LOGICAL REASONING

1.

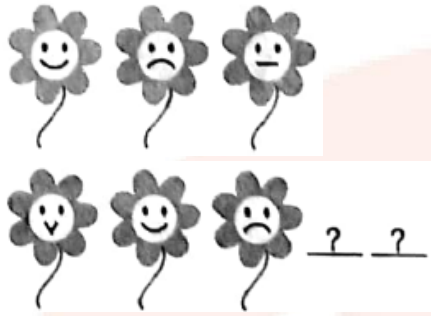

Find the next figures in the figure pattern given below.

[A] 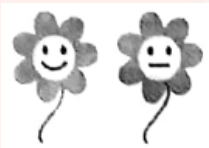

[B] 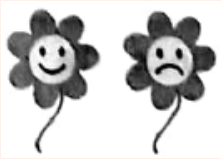

[C] 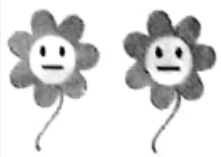

[D] 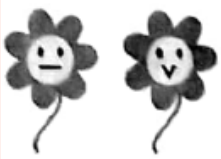

Ans. [D]

2.

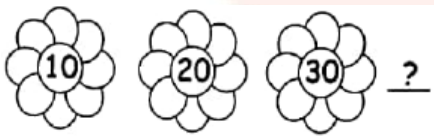

Complete the number pattern.

[A] 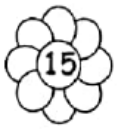

[B] 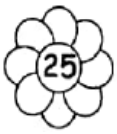

[C] 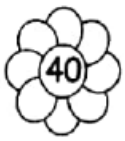

[D] 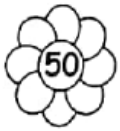

Ans [C]

3.

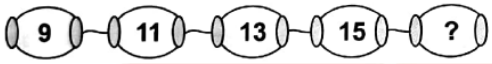

In the questions given below, the series with one or more terms figures are missing marked with '?'. Choose the correct option to replace the '?' mark(s).

[A] 19 **[B]** 18
[C] 17 **[D]** 20

Ans [C]

4. Number of the groups of 9 paper clips (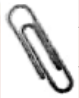) shown here is

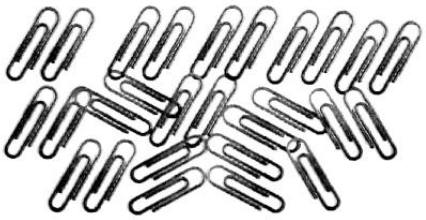

[A] 2 **[B]** 3
[C] 9 **[D]** 27

Ans [D]

5.

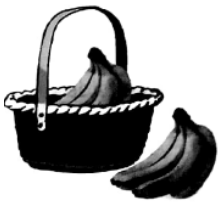

How many bananas are kept outside the basket?

[A] 1 **[B]** 2
[C] 3 **[D]** 4