My First Book of Go Exercises
Solution Sheet

Leandro Soriano Marcolino

Page 6–7

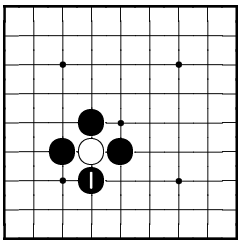

Black to play. Capture.

How many stones did you capture? 1

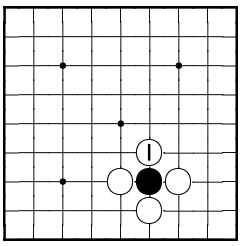

White to play. Capture.

How many stones did you capture? 1

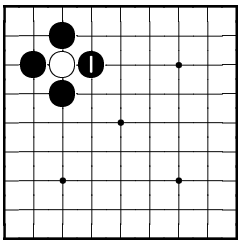

Black to play. Capture.

How many stones did you capture? 1

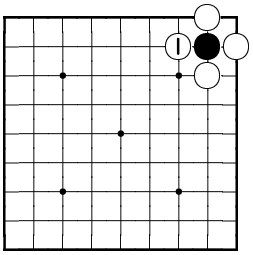

White to play. Capture.

How many stones did you capture? 1

Page 8–9

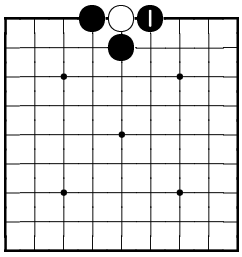

Black to play. Capture.

How many stones did you capture? 1

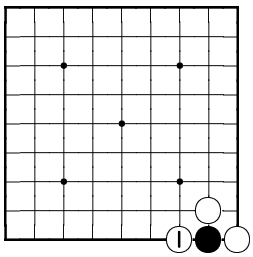

White to play. Capture.

How many stones did you capture? 1

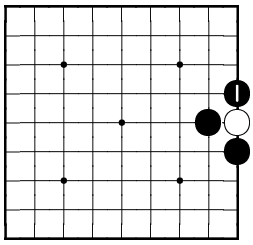

Black to play. Capture.

How many stones did you capture? 1

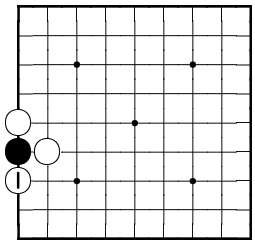

White to play. Capture.

How many stones did you capture? 1

Page 10–11

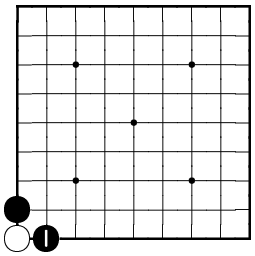

Black to play. Capture.

How many stones did you capture? 1

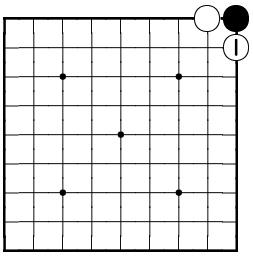

White to play. Capture.

How many stones did you capture? 1

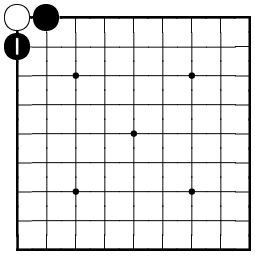

Black to play. Capture.

How many stones did you capture? 1

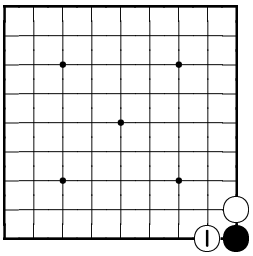

White to play. Capture.

How many stones did you capture? 1

Page 12–13

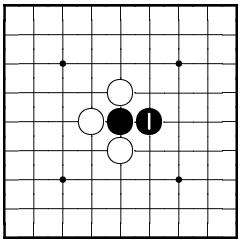

Black to play. Defend.

How many stones did you save?
1

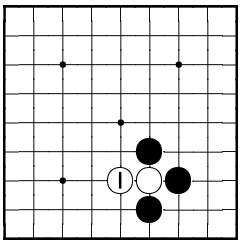

White to play. Defend.

How many stones did you save?
1

Black to play. Defend.

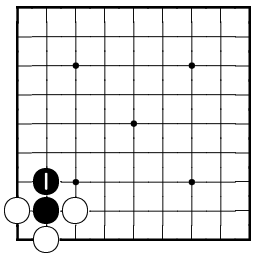

How many stones did you save?
1

White to play. Defend.

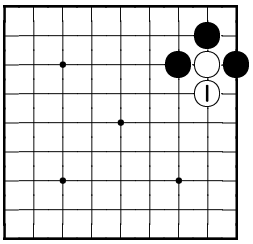

How many stones did you save?
1

Page 14–15

Black to play. Defend.

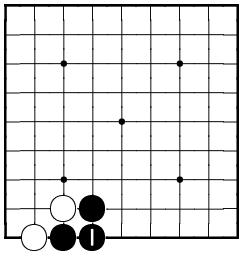

How many stones did you save?
1

White to play. Defend.

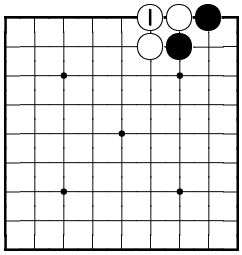

How many stones did you save?
1

Black to play. Defend.

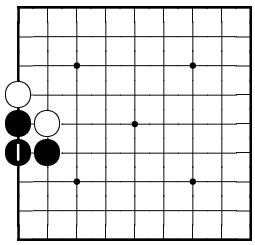

How many stones did you save?
1

White to play. Defend.

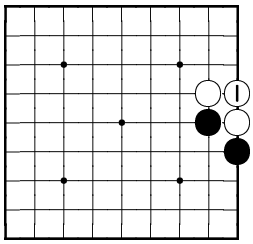

How many stones did you save?
1

Page 16

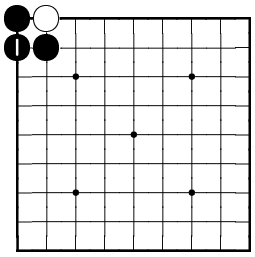

Black to play. Defend.

How many stones did you save?
1

Or

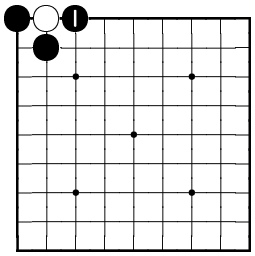

Black to play. Defend.

How many stones did you save?
1

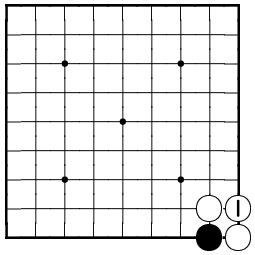

White to play. Defend.

How many stones did you save?
1

Or

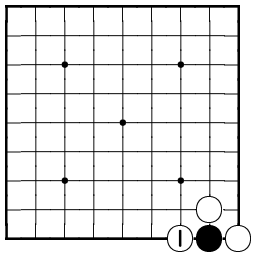

White to play. Defend.

How many stones did you save?
1

Page 17

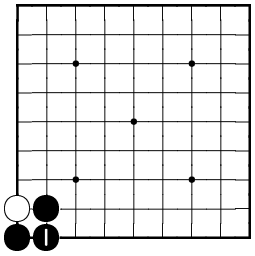

Black to play. Defend.

How many stones did you save?
1

Or

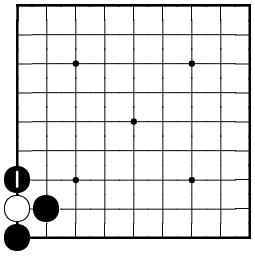

Black to play. Defend.

How many stones did you save?
1

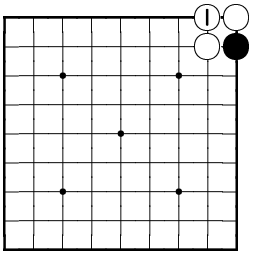

White to play. Defend.

How many stones did you save?
1

Or

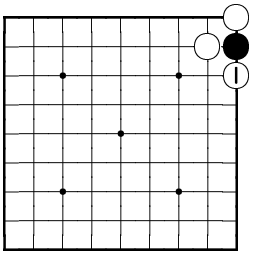

White to play. Defend.

How many stones did you save?
1

Page 18–19

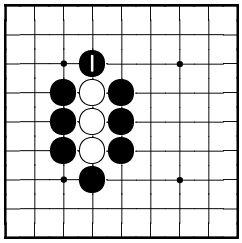

Black to play. Capture.

How many stones did you capture? 3

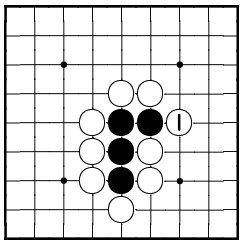

White to play. Capture.

How many stones did you capture? 4

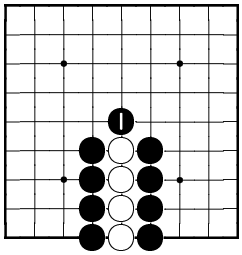

Black to play. Capture.

How many stones did you capture? 4

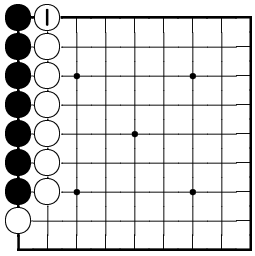

White to play. Capture.

How many stones did you capture? 7

Page 20–21

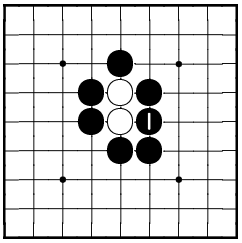

Black to play. Capture.

How many stones did you capture? 2

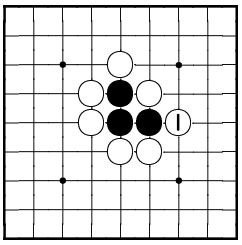

White to play. Capture.

How many stones did you capture? 3

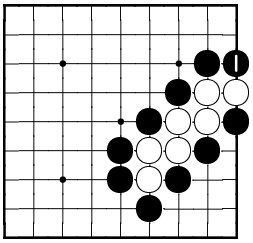

Black to play. Capture.

How many stones did you capture? 7

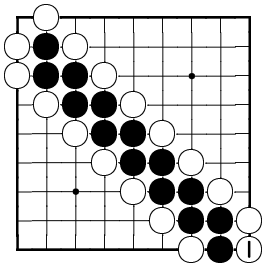

White to play. Capture.

How many stones did you capture? 14

Page 22–23

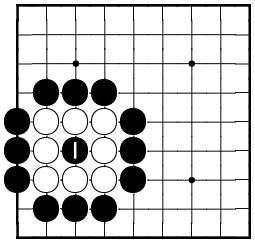

Black to play. Capture.

How many stones did you capture? 8

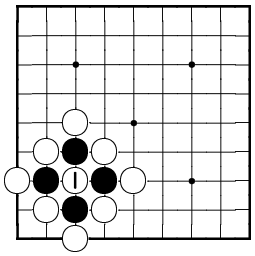

White to play. Capture.

How many stones did you capture? 4

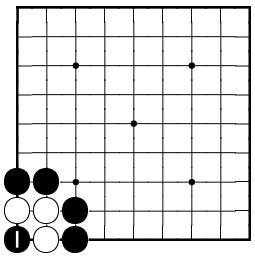

Black to play. Capture.

How many stones did you capture? 3

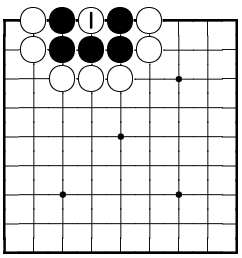

White to play. Capture.

How many stones did you capture? 5

Page 24–25

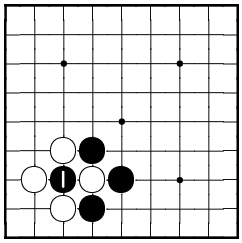

Black to play. Capture.

How many stones did you capture? 1

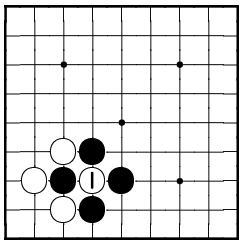

White to play. Capture.

How many stones did you capture? 1

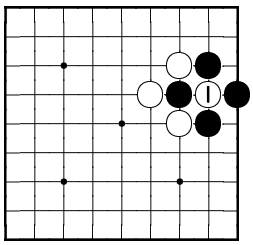

White to play. Capture.

How many stones did you capture? 1

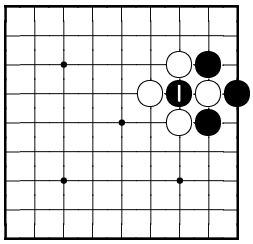

Black to play. Capture.

How many stones did you capture? 1

Page 26–27

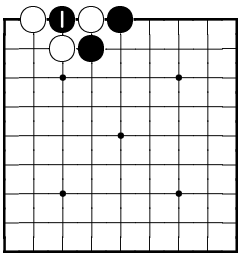

Black to play. Capture.

How many stones did you capture? 1

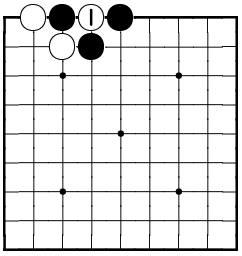

White to play. Capture.

How many stones did you capture? 1

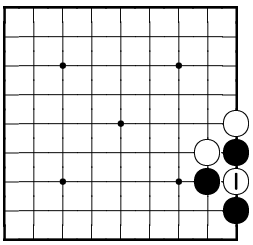

White to play. Capture.

How many stones did you capture? 1

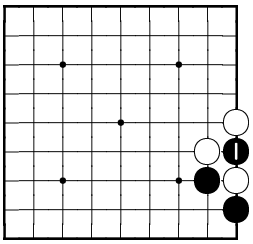

Black to play. Capture.

How many stones did you capture? 1

Page 28–29

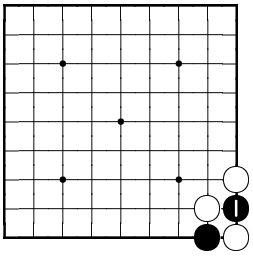

Black to play. Capture.

How many stones did you capture? 1

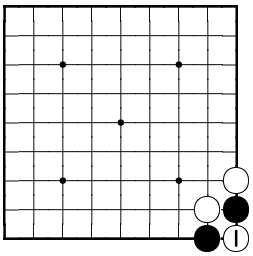

White to play. Capture.

How many stones did you capture? 1

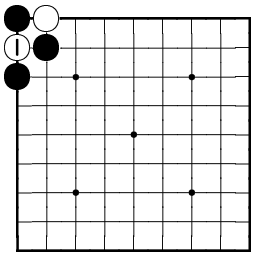

White to play. Capture.

How many stones did you capture? 1

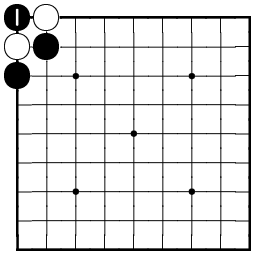

Black to play. Capture.

How many stones did you capture? 1

Page 30–31

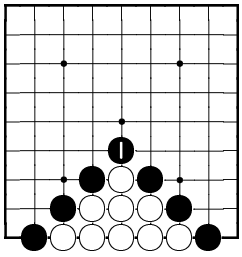

Black to play. Capture.

How many stones did you capture? 9

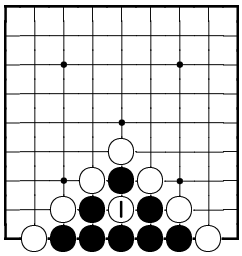

White to play. Capture.

How many stones did you capture? 8

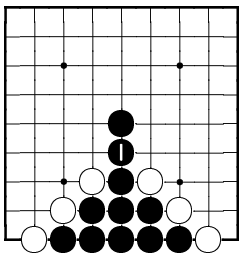

Black to play. Defend.

How many stones did you save? 9

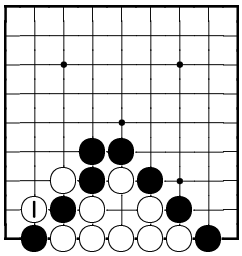

White to play. Defend.

How many stones did you save? 8

Page 32, 34

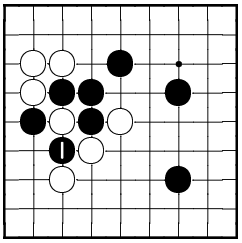

Black to play. Capture.

How many stones did you capture? 1

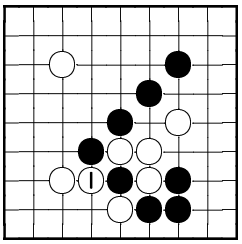

White to play. Capture.

How many stones did you capture? 1

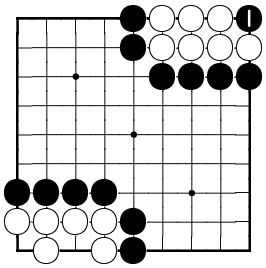

Black to play. Capture.

How many stones did you capture? 7

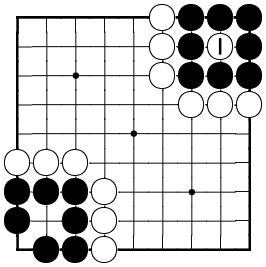

White to play. Capture.

How many stones did you capture? 8

Page 35–36

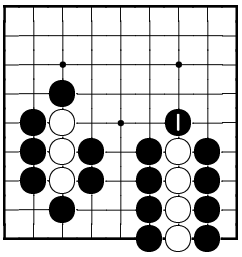

Black to play. Capture the biggest group.

How many stones did you capture? 4

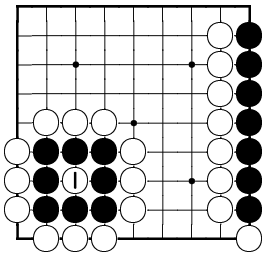

White to play. Capture the biggest group.

How many stones did you capture? 8

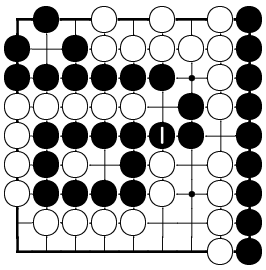

Black to play. Defend the biggest group.

How many stones did you save? 10

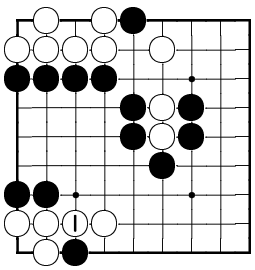

White to play. Defend the biggest group.

How many stones did you save? 4

Page 37–38

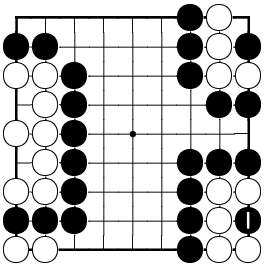

Black to play. Capture the biggest group.

How many stones did you capture? 5

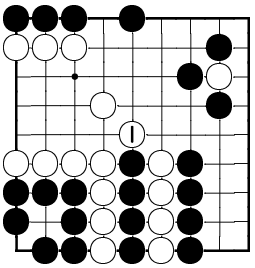

White to play. Capture the biggest group.

How many stones did you capture? 4

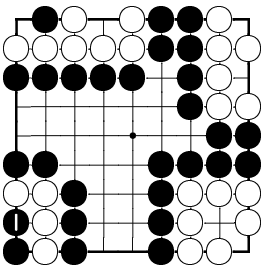

Black to play. Capture.

How many stones did you capture? 4

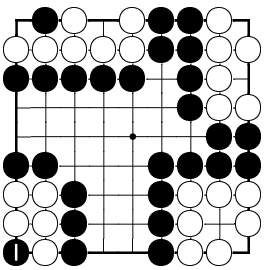

Black to play. Capture.

How many stones did you capture? 5

Page 39–40

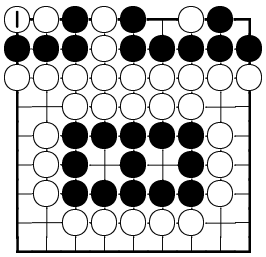

White to play. Capture.

How many stones did you capture? 4

White to play. Capture.

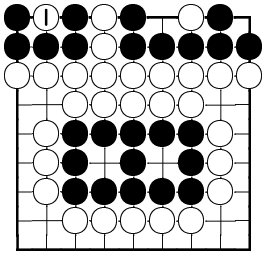

How many stones did you capture? 5

Black to play. Defend your group.

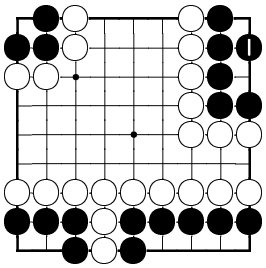

How many stones did you defend? 5

White to play. Kill 3 groups.

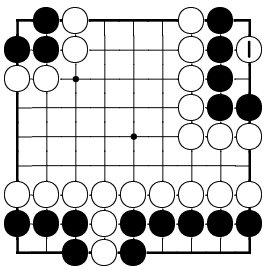

How many stones will be captured? 12

Page 43–44

Black to play. Kill 1 group.

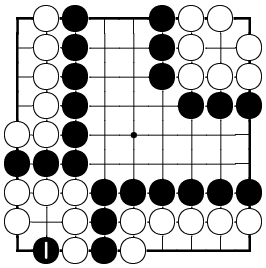

How many stones will be captured? 6

White to play. Defend your group.

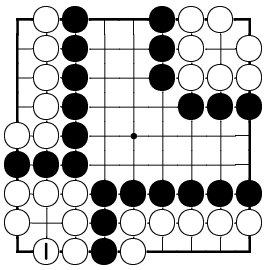

How many stones did you save? 6

White to play. Kill 2 groups.

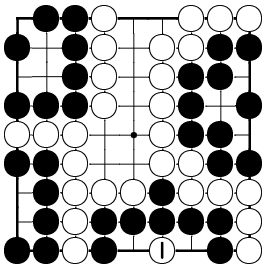

How many stones will be captured? 14

Black to play. Defend 1 group.

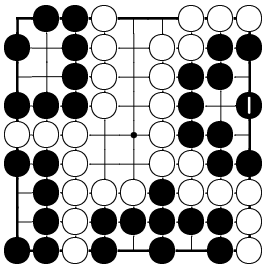

How many stones did you save? 9

Page 47

In the following exercises, there are multiple different ways to organise the calculation, with the same final result. We only show examples.

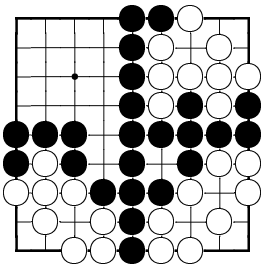

Count Territory

White has $\underline{4} + \underline{4} + \underline{5} = \underline{13}$ points.

Black has $\underline{4} \times \underline{4} + \underline{3} = \underline{19}$ points.

Black wins.

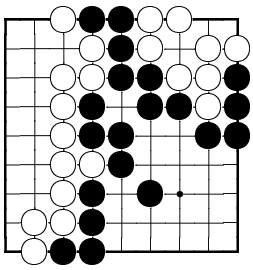

Count Territory

White has $\underline{7} \times \underline{2} + \underline{3} + \underline{3} = \underline{20}$ points.

Black has $\underline{4} \times \underline{3} + \underline{9} = \underline{21}$ points.

Or

Black has $\underline{5} \times \underline{2} + \underline{11} = \underline{21}$ points.

Black wins.

Page 49

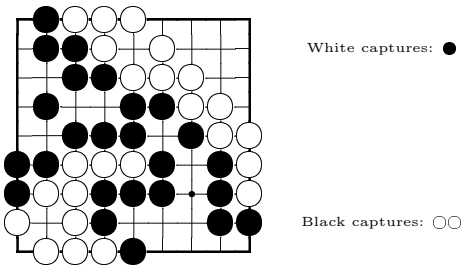

Count Score

White has $\underline{13} - \underline{2} + \underline{6.5} = \underline{17.5}$ points.

Black has $\underline{19} - \underline{1} = \underline{18}$ points.

Black wins.

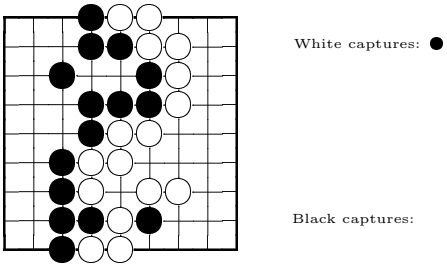

Count Score

White has $\underline{27} - \underline{0} + \underline{6.5} = \underline{33.5}$ points.

Black has $\underline{24} - \underline{2} = \underline{22}$ points.

White wins.