DeepLearning.AI

Math for Machine Learning

Linear algebra - Week 1

Systems of linear equations

Singular and non-singular matrices

Determinants

Rank of a matrix

Row reduction

Null space

DeepLearning.AI

System of Linear Equations

Machine learning motivation

Neural networks - Matrix operations

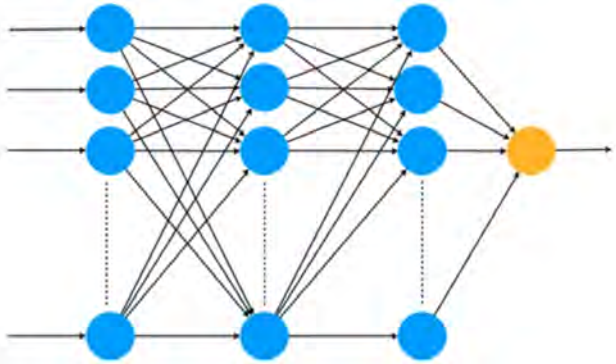

Neural networks - Matrix operations

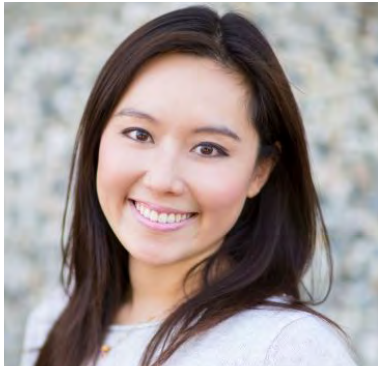

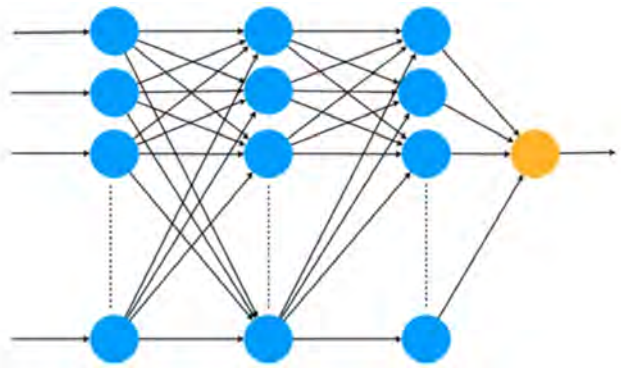

Neural networks - Matrix operations

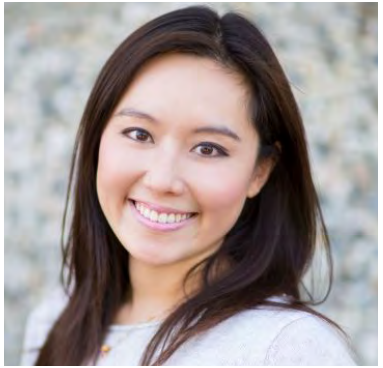

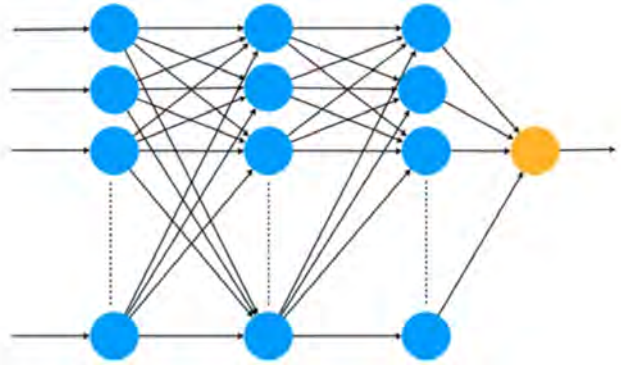

Yes, it's a face

Neural networks - Matrix operations

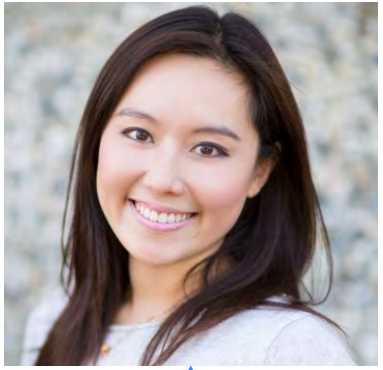

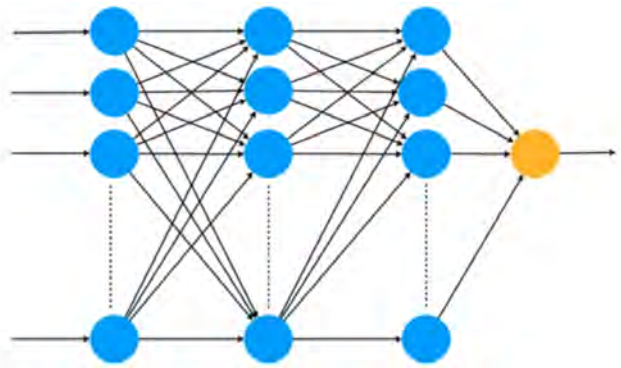

Yes, it's a face

Matrix

Neural networks - Matrix operations

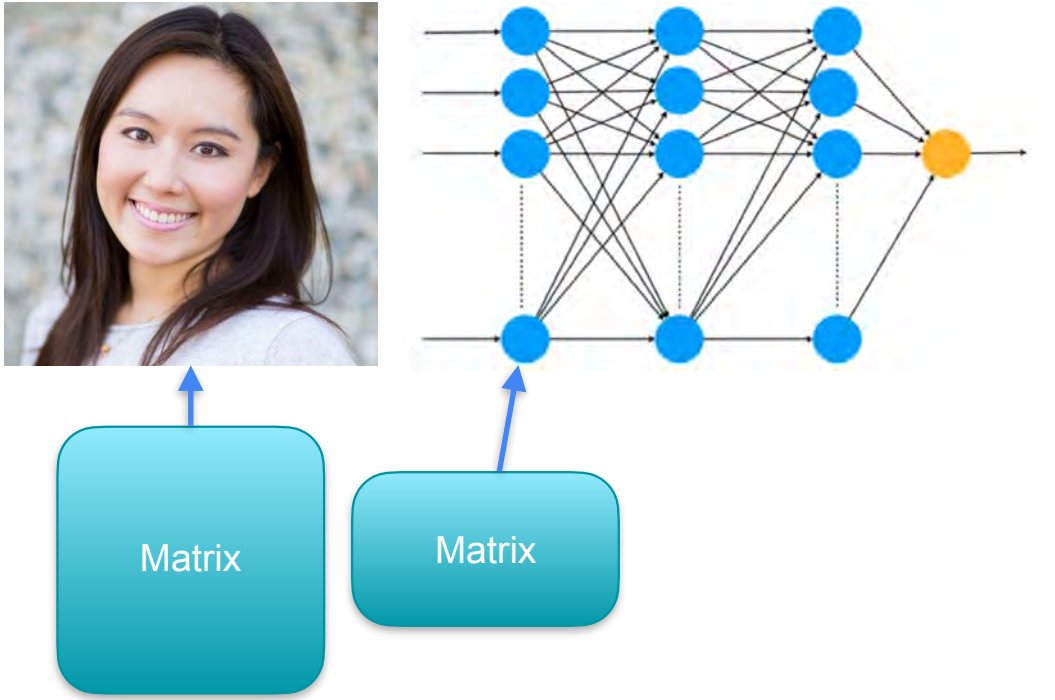

Yes, it's a face

Neural networks - Matrix operations

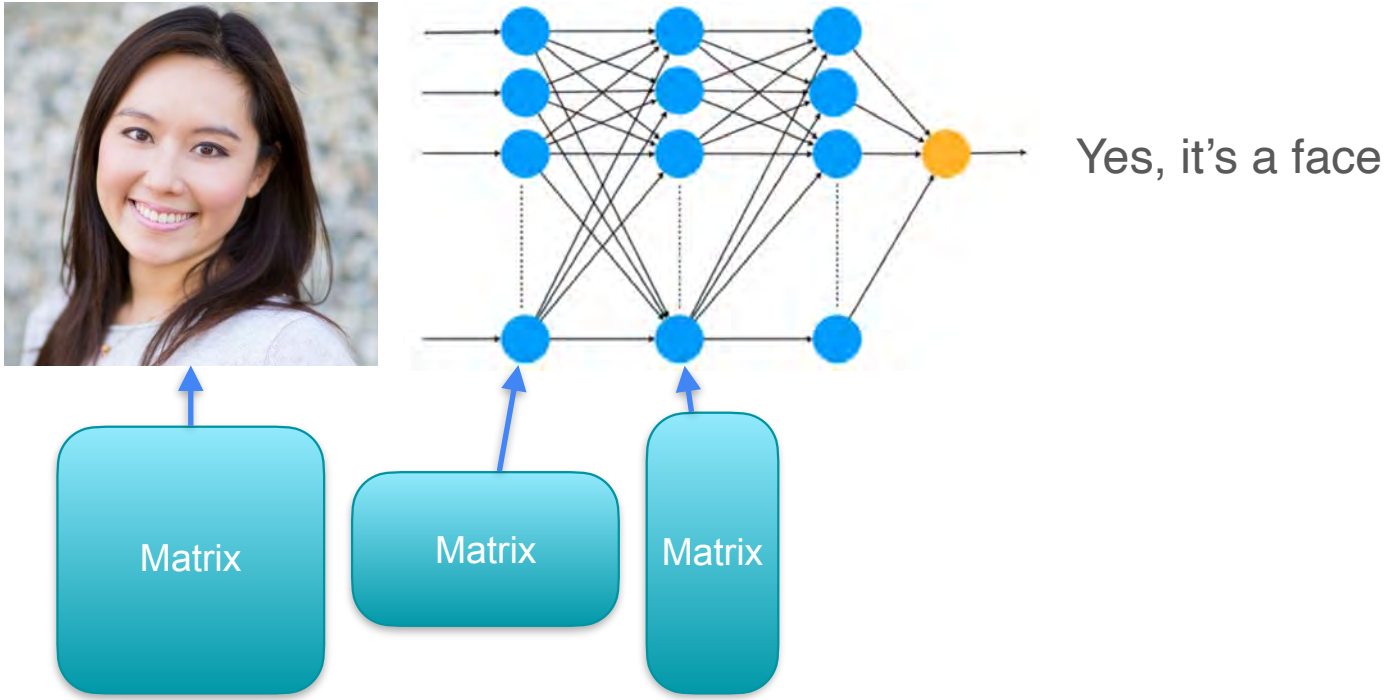

Neural networks - Matrix operations

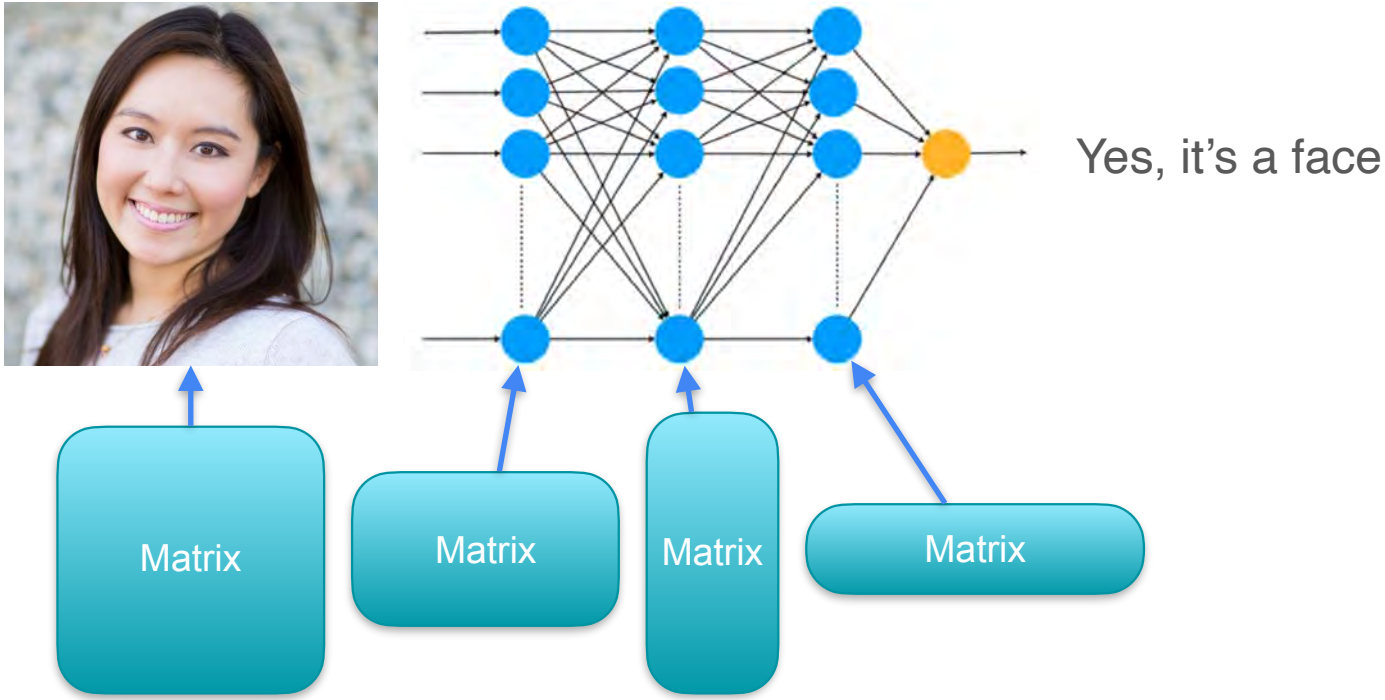

Neural networks - image recognition

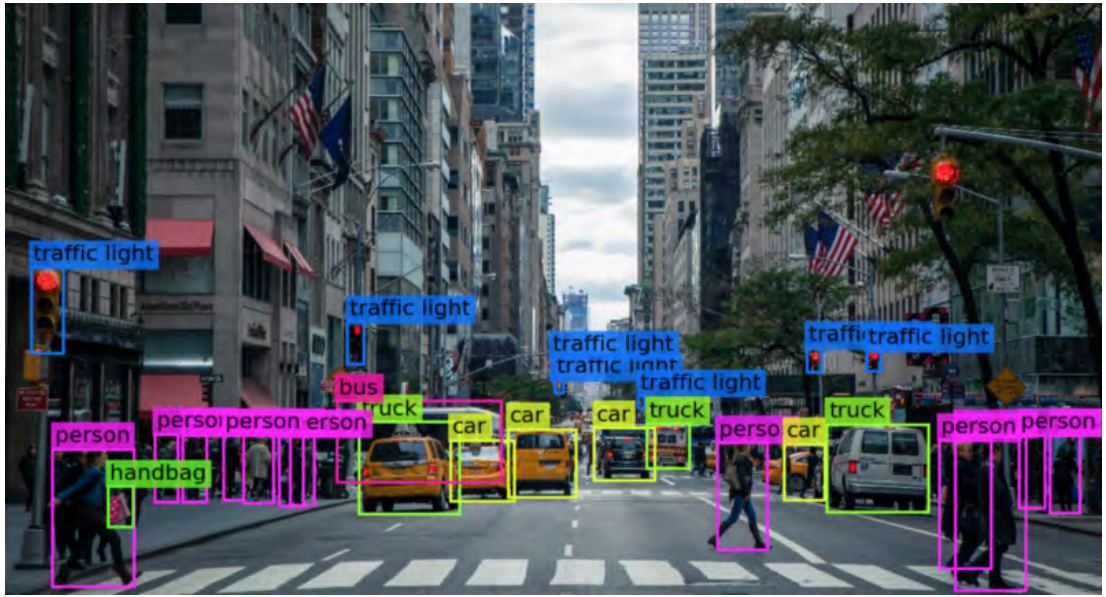

Image recognition in a busy street in New York.

- Image recognition: Getting the computer to see images and recognize what is on them.

DeepLearning.AI

System of Linear Equations

System of sentences

Systems of sentences

Systems of sentences

System 1

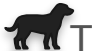
The dog is **black**

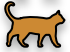
The cat is **orange**

Systems of sentences

System 1

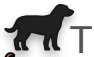
The dog is **black**

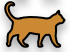
The cat is **orange**

System 2

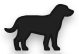
The dog is **black**

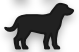
The dog is **black**

Systems of sentences

System 1

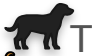
The dog is **black**

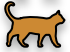
The cat is **orange**

System 2

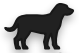
The dog is **black**

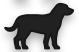
The dog is **black**

System 3

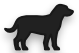
The dog is **black**

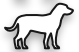
The dog is **white**

Systems of sentences

System 1

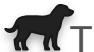
The dog is **black**

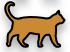
The cat is **orange**

System 2

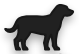
The dog is **black**

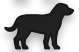
The dog is **black**

System 3

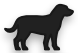
The dog is **black**

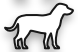
The dog is **white**

Complete

Systems of sentences

System 1

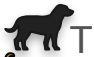
The dog is **black**

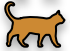
The cat is **orange**

Complete

System 2

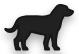
The dog is **black**

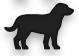
The dog is **black**

Redundant

System 3

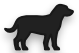
The dog is **black**

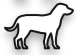
The dog is **white**

Systems of sentences

System 1

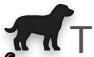
The dog is **black**

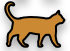
The cat is **orange**

Complete

System 2

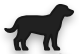
The dog is **black**

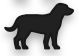
The dog is **black**

Redundant

System 3

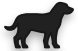
The dog is **black**

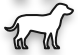
The dog is **white**

Contradictory

Systems of sentences

System 1

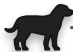
The dog is **black**

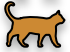
The cat is **orange**

Complete

System 2

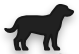
The dog is **black**

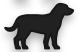
The dog is **black**

Redundant

Singular

System 3

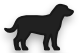
The dog is **black**

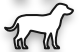
The dog is **white**

Contradictory

Singular

Systems of sentences

System 1

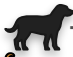
The dog is **black**

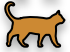
The cat is **orange**

Complete

Non-singular

System 2

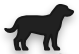
The dog is **black**

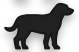
The dog is **black**

Redundant

Singular

System 3

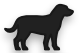
The dog is **black**

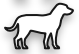
The dog is **white**

Contradictory

Singular

Systems of sentences

System 1

The dog is **black**
The cat is **orange**
The bird is **red**

System 2

The dog is **black**
The dog is **black**
The bird is **red**

System 3

The dog is **black**
The dog is **black**
The dog is **black**

System 4

The dog is **black**
The dog is **white**
The bird is **red**

Systems of sentences

System 1

The dog is **black**
The cat is **orange**
The bird is **red**

Complete

Non-singular

System 2

The dog is **black**
The dog is **black**
The bird is **red**

System 3

The dog is **black**
The dog is **black**
The dog is **black**

System 4

The dog is **black**
The dog is **white**
The bird is **red**

Systems of sentences

System 1

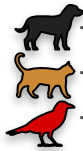

The dog is **black**
The cat is **orange**
The bird is **red**

Complete

Non-singular

System 2

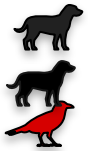

The dog is **black**
The dog is **black**
The bird is **red**

Redundant

Singular

System 3

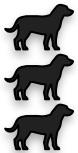

The dog is **black**
The dog is **black**
The dog is **black**

System 4

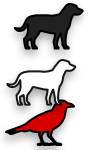

The dog is **black**
The dog is **white**
The bird is **red**

Systems of sentences

System 1

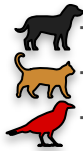

The dog is **black**
The cat is **orange**
The bird is **red**

Complete

Non-singular

System 2

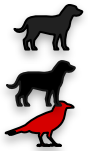

The dog is **black**
The dog is **black**
The bird is **red**

Redundant

Singular

System 3

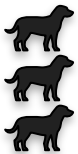

The dog is **black**
The dog is **black**
The dog is **black**

Redundant

Singular

System 4

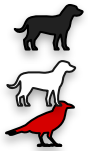

The dog is **black**
The dog is **white**
The bird is **red**

Systems of sentences

System 1	System 2	System 3	System 4
The dog is **black**	The dog is **black**	The dog is **black**	The dog is **black**
The cat is **orange**	The dog is **black**	The dog is **black**	The dog is **white**
The bird is **red**	The bird is **red**	The dog is **black**	The bird is **red**
Complete	Redundant	Redundant	Contradictory
Non-singular	**Singular**	**Singular**	**Singular**

Quiz: Systems of sentences

Given this system:

- Between the dog, the cat, and the bird, one is red.
- Between the dog and the cat, one is orange.
- The dog is black.

Problem 1:

What color is the bird?

Problem 2:

Is this system singular or non-singular?

Solution: Systems of information

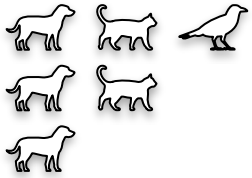

Given this system:

- Between the dog, the cat, and the bird, one is red.
- Between the dog and the cat, one is orange.
- The dog is black.

Solution: Systems of information

Given this system:

- Between the dog, the cat, and the bird, one is red.
- Between the dog and the cat, one is orange.
- The dog is black.

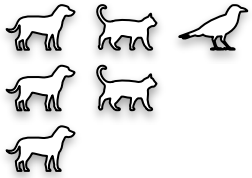

Solution 1:

Solution: Systems of information

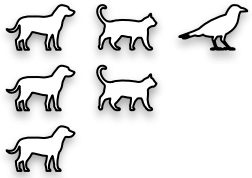

Given this system:

- Between the dog, the cat, and the bird, one is red.
- Between the dog and the cat, one is orange.
- The dog is black.

Solution 1:

The bird is red. 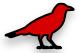

Solution: Systems of information

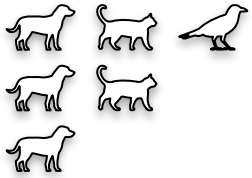

Given this system:

- Between the dog, the cat, and the bird, one is red.
- Between the dog and the cat, one is orange.
- The dog is black.

Solution 1:

The bird is red. 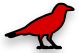

Solution: Systems of information

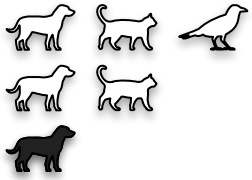

Given this system:

- Between the dog, the cat, and the bird, one is red.
- Between the dog and the cat, one is orange.
- The dog is black.

Solution 1:

The bird is red. 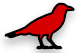

Solution: Systems of information

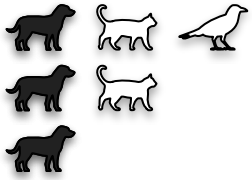

Given this system:

- Between the dog, the cat, and the bird, one is red.
- Between the dog and the cat, one is orange.
- The dog is black.

Solution 1:

The bird is red. 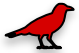

Solution: Systems of information

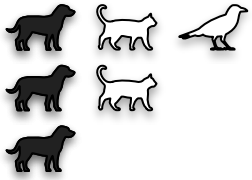

Given this system:

- Between the dog, the cat, and the bird, one is red.
- Between the dog and the cat, one is orange.
- The dog is black.

Solution 1:

The bird is red. 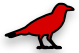

Solution: Systems of information

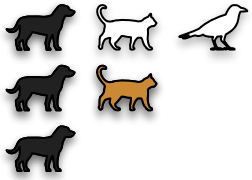

Given this system:

- Between the dog, the cat, and the bird, one is red.
- Between the dog and the cat, one is orange.
- The dog is black.

Solution 1:

The bird is red. 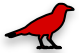

Solution: Systems of information

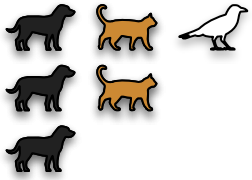

Given this system:

- Between the dog, the cat, and the bird, one is red.
- Between the dog and the cat, one is orange.
- The dog is black.

Solution 1:

The bird is red. 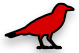

Solution: Systems of information

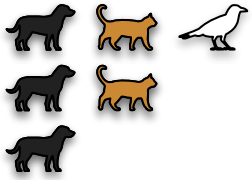

Given this system:

- Between the dog, the cat, and the bird, one is red.
- Between the dog and the cat, one is orange.
- The dog is black.

Solution 1:

The bird is red. 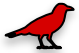

Solution: Systems of information

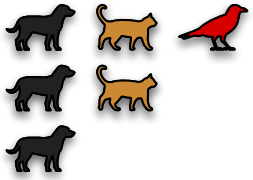

Given this system:

- Between the dog, the cat, and the bird, one is red.
- Between the dog and the cat, one is orange.
- The dog is black.

Solution 1:

The bird is red. 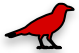

Solution: Systems of information

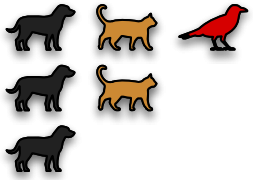

Given this system:

- Between the dog, the cat, and the bird, one is red.
- Between the dog and the cat, one is orange.
- The dog is black.

Solution 1:

The bird is red. 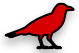

Solution 2:

It is non-singular. 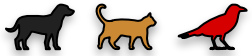

DeepLearning.AI

System of Linear Equations

System of equations

Sentences → Equations

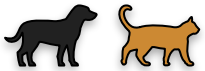

Sentences

Between the dog and the cat, one is black.

Sentences → Equations

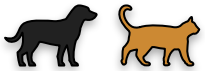

Sentences

Between the dog and the cat, one is black.

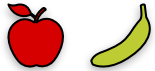

Sentences with numbers

The price of an apple and a banana is $10.

Sentences → Equations

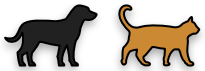

Sentences

Between the dog and the cat, one is black.

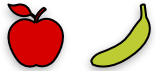

Sentences with numbers

The price of an apple and a banana is $10.

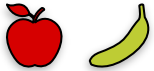

Equations

$a + b = 10$

Quiz: Systems of equations 1

You go two days in a row and collect this information:

- **Day 1:** You bought an apple and a banana and they cost $10.
- **Day 2:** You bought an apple and two bananas and they cost $12.

Question: How much does each fruit cost?

Solution: Systems of equations 1

- **Day 1:** You bought an apple and a banana and they cost $10.

- **Day 2:** You bought an apple and two bananas and they cost $12.

- **Solution:** An apple costs $8, a banana costs $2.

Solution: Systems of equations 1

- **Day 1:** You bought an apple and a banana and they cost $10.

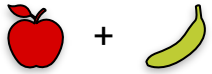 + = $10

- **Day 2:** You bought an apple and two bananas and they cost $12.

- **Solution:** An apple costs $8, a banana costs $2.

Solution: Systems of equations 1

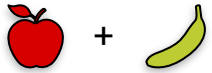

- **Day 1:** You bought an apple and a banana and they cost $10.

+ = $10

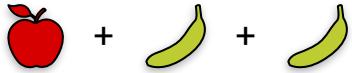

- **Day 2:** You bought an apple and two bananas and they cost $12.

+ + = $12

- **Solution:** An apple costs $8, a banana costs $2.

Solution: Systems of equations 1

- **Day 1:** You bought an apple and a banana and they cost $10.

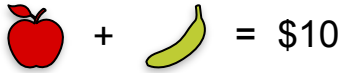

- **Day 2:** You bought an apple and two bananas and they cost $12.

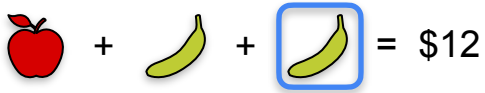

- **Solution:** An apple costs $8, a banana costs $2.

Solution: Systems of equations 1

- **Day 1:** You bought an apple and a banana and they cost $10.

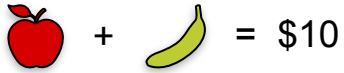

- **Day 2:** You bought an apple and two bananas and they cost $12.

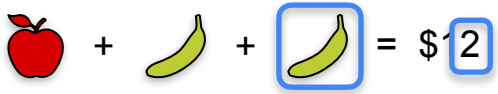

- **Solution:** An apple costs $8, a banana costs $2.

Solution: Systems of equations 1

- **Day 1:** You bought an apple and a banana and they cost $10.

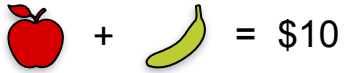

- **Day 2:** You bought an apple and two bananas and they cost $12.

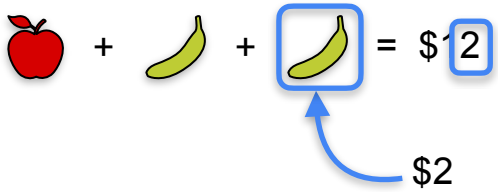

- **Solution:** An apple costs $8, a banana costs $2.

Solution: Systems of equations 1

- **Day 1:** You bought an apple and a banana and they cost $10.

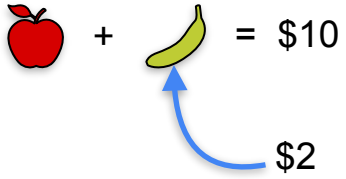

- **Day 2:** You bought an apple and two bananas and they cost $12.

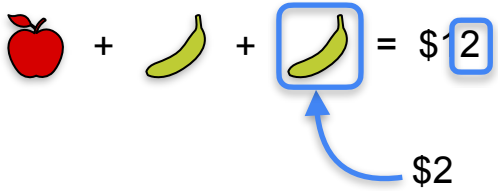

- **Solution:** An apple costs $8, a banana costs $2.

Solution: Systems of equations 1

- **Day 1:** You bought an apple and a banana and they cost $10.

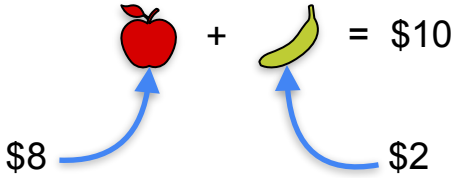

- **Day 2:** You bought an apple and two bananas and they cost $12.

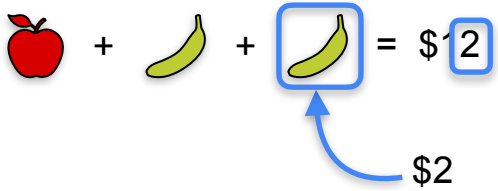

- **Solution:** An apple costs $8, a banana costs $2.

Quiz: Systems of equations 2

You go two days in a row and collect this information:

- **Day 1:** You bought an apple and a banana and they cost $10.
- **Day 2:** You bought two apples and two bananas and they cost $20.

Question: How much does each fruit cost?

Solution: Systems of equations 2

- **Day 1:** You bought an apple and a banana and they cost $10.

- **Day 2:** You bought two apples and two bananas and they cost $20.

Solution: Systems of equations 2

- **Day 1:** You bought an apple and a banana and they cost $10.

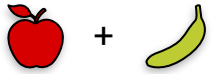 + = $10

- **Day 2:** You bought two apples and two bananas and they cost $20.

Solution: Systems of equations 2

- **Day 1:** You bought an apple and a banana and they cost $10.

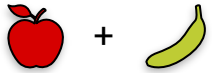

+ = $10

- **Day 2:** You bought two apples and two bananas and they cost $20.

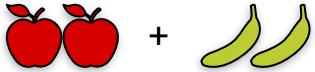

+ = $20

Solution: Systems of equations 2

- **Day 1:** You bought an apple and a banana and they cost $10.

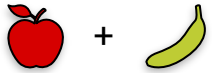

+ = $10

- **Day 2:** You bought two apples and two bananas and they cost $20.

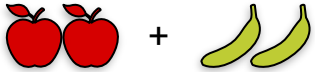

+ = $20

Same thing!!!

Solution: Systems of equations 2

- **Day 1:** You bought an apple and a banana and they cost $10.

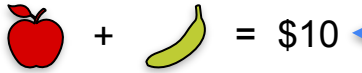

- **Day 2:** You bought two apples and two bananas and they cost $20.

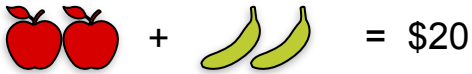

Same thing!!!

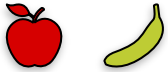

8 2

Solution: Systems of equations 2

- **Day 1:** You bought an apple and a banana and they cost $10.

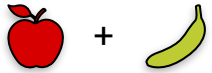 + = $10

- **Day 2:** You bought two apples and two bananas and they cost $20.

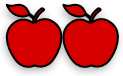 + 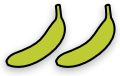 = $20

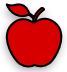

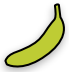

Same thing!!!

8 2

5 5

Solution: Systems of equations 2

- **Day 1:** You bought an apple and a banana and they cost $10.

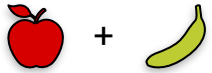 + = $10

- **Day 2:** You bought two apples and two bananas and they cost $20.

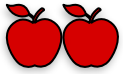 + 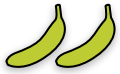 = $20

Same thing!!!

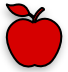	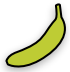
8	2
5	5
8.3	1.7

Solution: Systems of equations 2

- **Day 1:** You bought an apple and a banana and they cost $10.

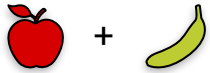 + = $10

- **Day 2:** You bought two apples and two bananas and they cost $20.

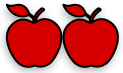 + 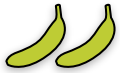 = $20

Same thing!!!

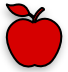	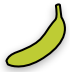
8	2
5	5
8.3	1.7
0	10

Solution: Systems of equations 2

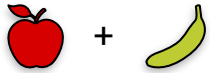

- **Day 1:** You bought an apple and a banana and they cost $10.

+ = $10

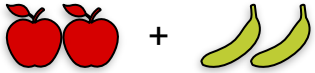

- **Day 2:** You bought two apples and two bananas and they cost $20.

+ = $20

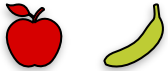

Same thing!!!

8	2
5	5
8.3	1.7
0	10

Infinitely many solutions!

Quiz: Systems of equations 3

You go two days in a row and collect this information:

- **Day 1:** You bought an apple and a banana and they cost $10.
- **Day 2:** You bought two apples and two bananas and they cost $24.

Question: How much does each fruit cost?

Solution: Systems of equations 3

- **Day 1:** You bought an apple and a banana and they cost $10.

- **Day 2:** You bought two apples and two bananas and they cost $24.

Solution: Systems of equations 3

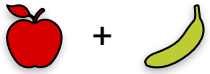

- **Day 1:** You bought an apple and a banana and they cost $10.

+ = $10

- **Day 2:** You bought two apples and two bananas and they cost $24.

Solution: Systems of equations 3

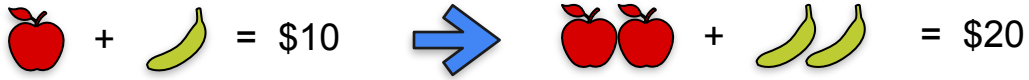

- **Day 1:** You bought an apple and a banana and they cost $10.

- **Day 2:** You bought two apples and two bananas and they cost $24.

Solution: Systems of equations 3

- **Day 1:** You bought an apple and a banana and they cost $10.

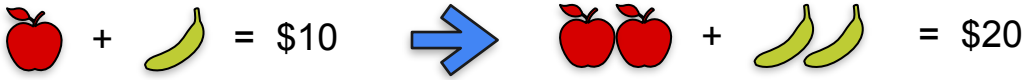

- **Day 2:** You bought two apples and two bananas and they cost $24.

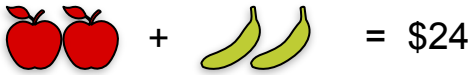

Solution: Systems of equations 3

- **Day 1:** You bought an apple and a banana and they cost $10.

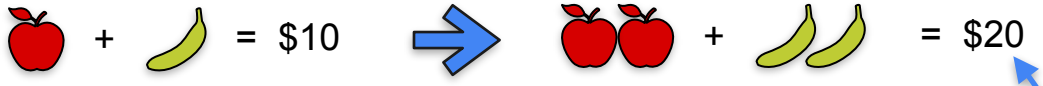

- **Day 2:** You bought two apples and two bananas and they cost $24.

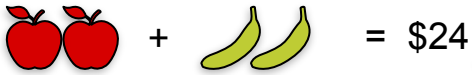

Contradiction!

Solution: Systems of equations 3

- **Day 1:** You bought an apple and a banana and they cost $10.

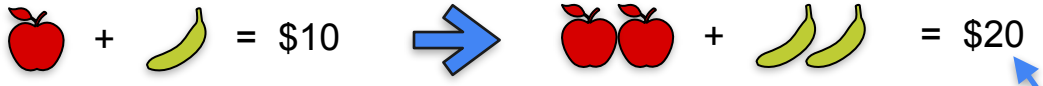

- **Day 2:** You bought two apples and two bananas and they cost $24.

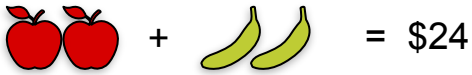

Contradiction!

No solutions!

Systems of equations

Systems of equations

System 1

- $a + b = 10$
- $a + 2b = 12$

Systems of equations

System 1

- $a + b = 10$
- $a + 2b = 12$

System 2

- $a + b = 10$
- $2a + 2b = 20$

Systems of equations

System 1

- $a + b = 10$
- $a + 2b = 12$

System 2

- $a + b = 10$
- $2a + 2b = 20$

System 3

- $a + b = 10$
- $2a + 2b = 24$

Systems of equations

System 1

- $a + b = 10$
- $a + 2b = 12$

System 2

- $a + b = 10$
- $2a + 2b = 20$

System 3

- $a + b = 10$
- $2a + 2b = 24$

Unique solution:

Systems of equations

System 1

- $a + b = 10$
- $a + 2b = 12$

Unique solution:

$a = 8$

$b = 2$

System 2

- $a + b = 10$
- $2a + 2b = 20$

System 3

- $a + b = 10$
- $2a + 2b = 24$

Systems of equations

System 1

- a + b = 10
- a + 2b = 12

Unique solution:

a = 8

b = 2

Complete

System 2

- a + b = 10
- 2a + 2b = 20

System 3

- a + b = 10
- 2a + 2b = 24

Systems of equations

System 1

- $a + b = 10$
- $a + 2b = 12$

Unique solution:

$a = 8$

$b = 2$

Complete

Non-singular

System 2

- $a + b = 10$
- $2a + 2b = 20$

System 3

- $a + b = 10$
- $2a + 2b = 24$

Systems of equations

System 1

- $a + b = 10$
- $a + 2b = 12$

Unique solution:

$a = 8$

$b = 2$

Complete

Non-singular

System 2

- $a + b = 10$
- $2a + 2b = 20$

Infinite solutions

System 3

- $a + b = 10$
- $2a + 2b = 24$

Systems of equations

System 1

- $a + b = 10$
- $a + 2b = 12$

Unique solution:

$a = 8$

$b = 2$

Complete

Non-singular

System 2

- $a + b = 10$
- $2a + 2b = 20$

Infinite solutions

$a = 8$

$b = 2$

System 3

- $a + b = 10$
- $2a + 2b = 24$

Systems of equations

System 1

- $a + b = 10$
- $a + 2b = 12$

Unique solution:

$a = 8$

$b = 2$

Complete

Non-singular

System 2

- $a + b = 10$
- $2a + 2b = 20$

Infinite solutions

$a = 8$, 7

$b = 2$, 3

System 3

- $a + b = 10$
- $2a + 2b = 24$

Systems of equations

System 1

- $a + b = 10$
- $a + 2b = 12$

Unique solution:

$a = 8$

$b = 2$

Complete

Non-singular

System 2

- $a + b = 10$
- $2a + 2b = 20$

Infinite solutions

$a = 8$	, 7	, 6
$b = 2$	3	4

System 3

- $a + b = 10$
- $2a + 2b = 24$

Systems of equations

System 1

- $a + b = 10$
- $a + 2b = 12$

Unique solution:

$a = 8$

$b = 2$

Complete

Non-singular

System 2

- $a + b = 10$
- $2a + 2b = 20$

Infinite solutions

$a = 8$	7	6	…
$b = 2$	3	4	

System 3

- $a + b = 10$
- $2a + 2b = 24$

Systems of equations

System 1

- $a + b = 10$
- $a + 2b = 12$

Unique solution:

$a = 8$

$b = 2$

Complete

Non-singular

System 2

- $a + b = 10$
- $2a + 2b = 20$

Infinite solutions

$a = 8$	7	6	…
$b = 2$	3	4	

Redundant

System 3

- $a + b = 10$
- $2a + 2b = 24$

Systems of equations

System 1

- $a + b = 10$
- $a + 2b = 12$

Unique solution:

$a = 8$

$b = 2$

Complete

Non-singular

System 2

- $a + b = 10$
- $2a + 2b = 20$

Infinite solutions

$a = 8, 7, 6 \ldots$

$b = 2, 3, 4$

Redundant

Singular

System 3

- $a + b = 10$
- $2a + 2b = 24$

Systems of equations

System 1

- $a + b = 10$
- $a + 2b = 12$

Unique solution:

$a = 8$

$b = 2$

Complete

Non-singular

System 2

- $a + b = 10$
- $2a + 2b = 20$

Infinite solutions

$a = 8$	7	6	…
$b = 2$	3	4	

Redundant

Singular

System 3

- $a + b = 10$
- $2a + 2b = 24$

No solution

Systems of equations

System 1

- $a + b = 10$
- $a + 2b = 12$

Unique solution:

$a = 8$

$b = 2$

Complete

Non-singular

System 2

- $a + b = 10$
- $2a + 2b = 20$

Infinite solutions

$a = 8, 7, 6 \ldots$

$b = 2, 3, 4$

Redundant

Singular

System 3

- $a + b = 10$
- $2a + 2b = 24$

No solution

Contradictory

Systems of equations

System 1

- $a + b = 10$
- $a + 2b = 12$

Unique solution:

$a = 8$

$b = 2$

Complete

Non-singular

System 2

- $a + b = 10$
- $2a + 2b = 20$

Infinite solutions

$a = 8, 7, 6 \ldots$

$b = 2, 3, 4$

Redundant

Singular

System 3

- $a + b = 10$
- $2a + 2b = 24$

No solution

Contradictory

Singular

What is a linear equation?

Linear

Non-linear

What is a linear equation?

Linear

$a + b = 10$

Non-linear

What is a linear equation?

Linear

$a + b = 10$

$2a + 3b = 15$

Non-linear

What is a linear equation?

Linear

$a + b = 10$

$2a + 3b = 15$

$3.4a - 48.99b + 2c = 122.5$

Non-linear

What is a linear equation?

Linear

$$a + b = 10$$

$$2a + 3b = 15$$

$$\boxed{3.4}a - \boxed{48.99}b + \boxed{2}c = \boxed{122.5}$$

Numbers

Non-linear

What is a linear equation?

Linear

$$a + b = 10$$

$$2a + 3b = 15$$

$$\boxed{3.4}a - \boxed{48.99}b + \boxed{2}c = \boxed{122.5}$$

Numbers

Non-linear

$$a^2 + b^2 = 10$$

What is a linear equation?

Linear

$$a + b = 10$$

$$2a + 3b = 15$$

$$\boxed{3.4}a - \boxed{48.99}b + \boxed{2}c = \boxed{122.5}$$

Numbers

Non-linear

$$a^2 + b^2 = 10$$

$$\sin(a) + b^5 = 15$$

What is a linear equation?

Linear

$$a + b = 10$$

$$2a + 3b = 15$$

$$\boxed{3.4}a - \boxed{48.99}b + \boxed{2}c = \boxed{122.5}$$

Numbers

Non-linear

$$a^2 + b^2 = 10$$

$$\sin(a) + b^5 = 15$$

$$2^a - 3^b = 0$$

What is a linear equation?

Linear

$$a + b = 10$$

$$2a + 3b = 15$$

$$\boxed{3.4}a - \boxed{48.99}b + \boxed{2}c = \boxed{122.5}$$

Numbers

Non-linear

$$a^2 + b^2 = 10$$

$$\sin(a) + b^5 = 15$$

$$2^a - 3^b = 0$$

$$ab^2 + \frac{b}{a} - \frac{3}{b} - \log(c) = 4^a$$

DeepLearning.AI

System of Linear Equations

System of equations as lines

Linear equation $\rightarrow$ line

Linear equation → line

$a + b = 10$

Linear equation → line

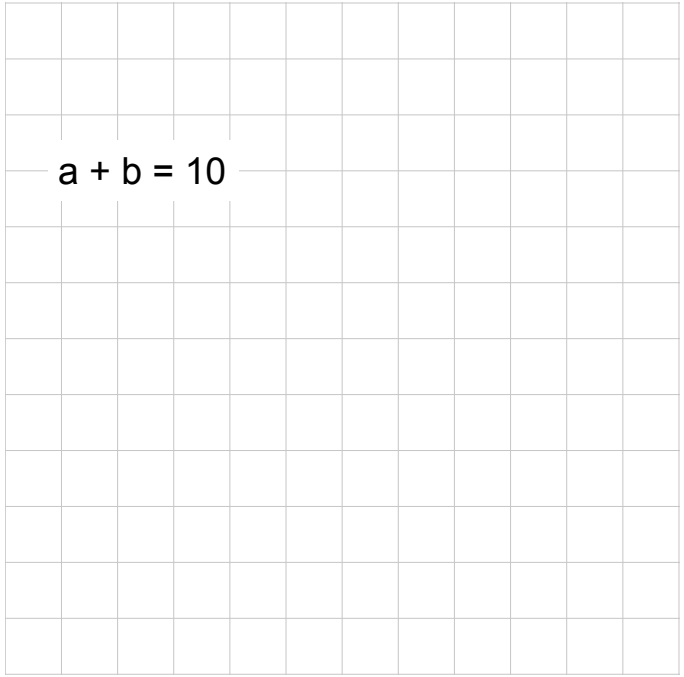

Linear equation → line

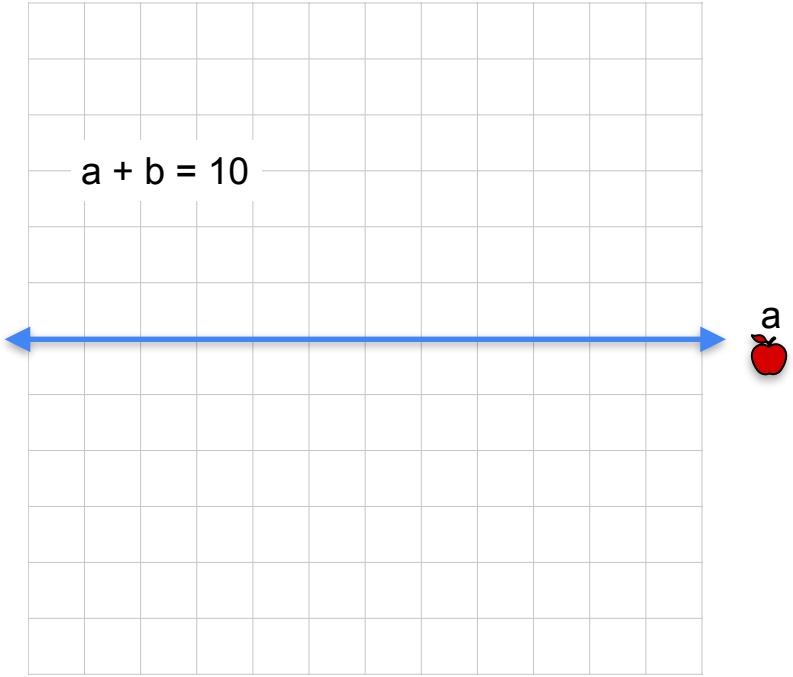

Linear equation → line

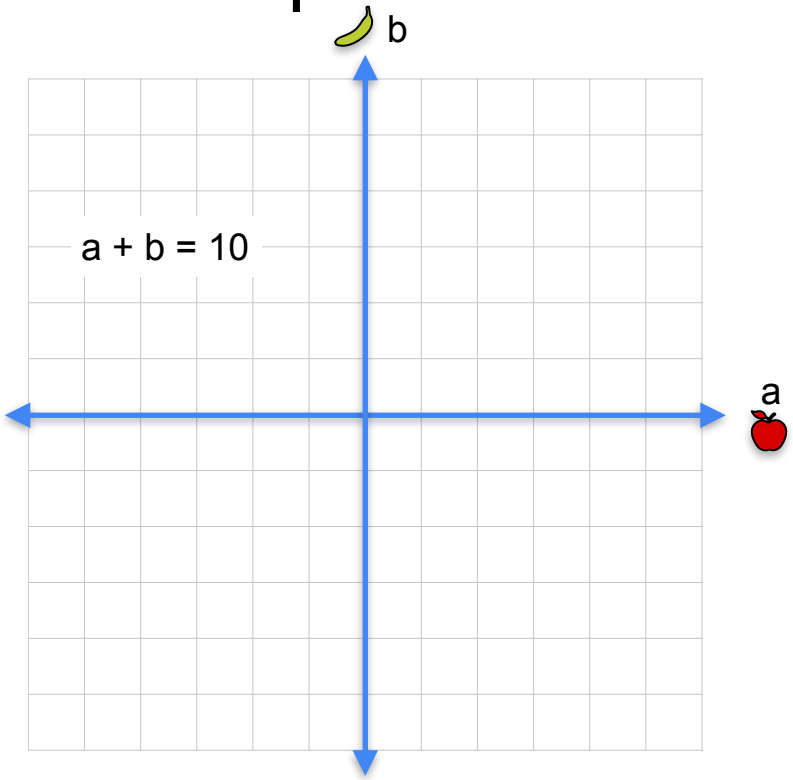

Linear equation → line

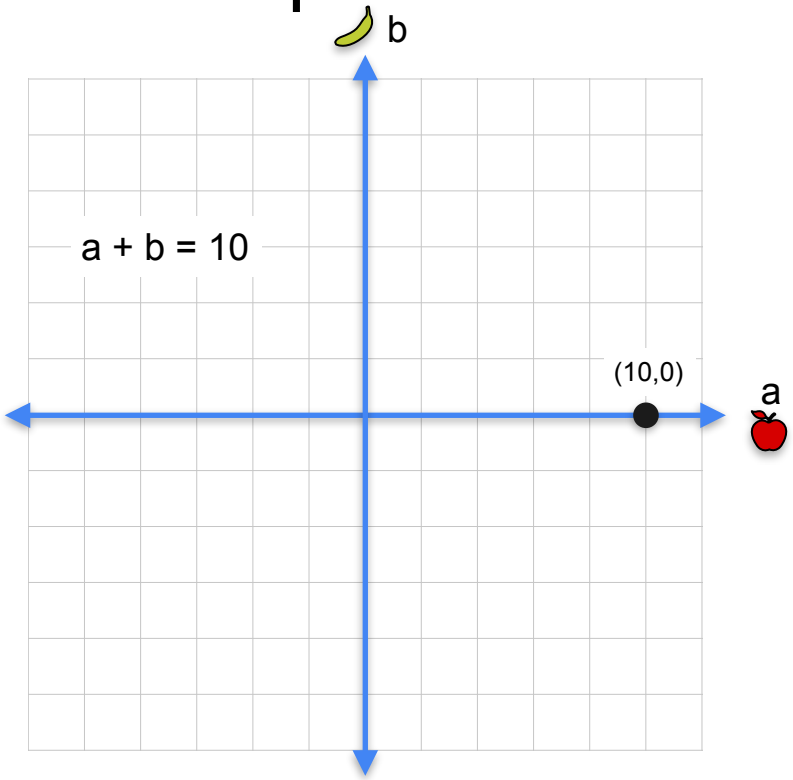

Linear equation → line

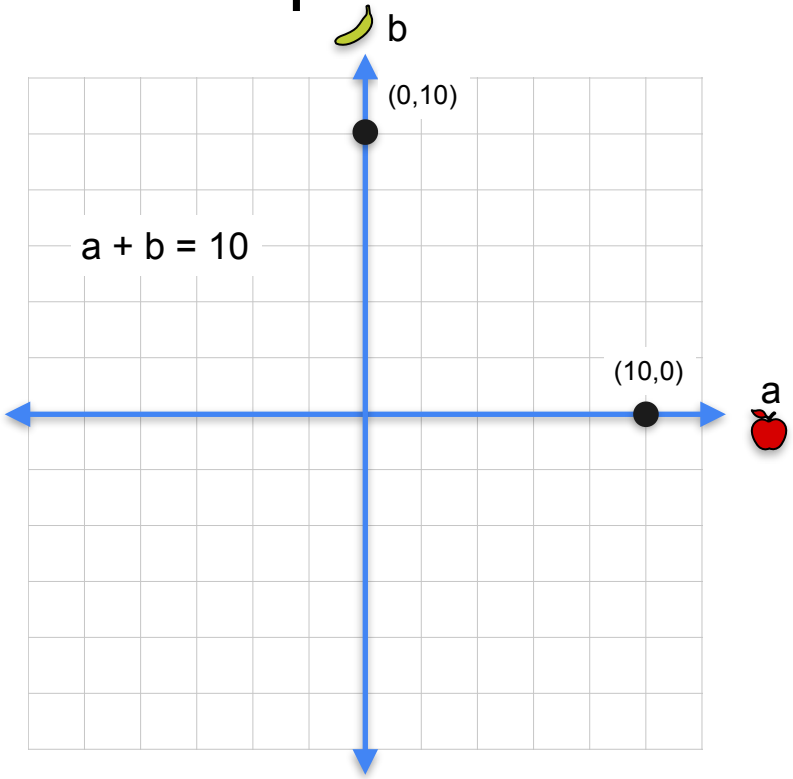

Linear equation → line

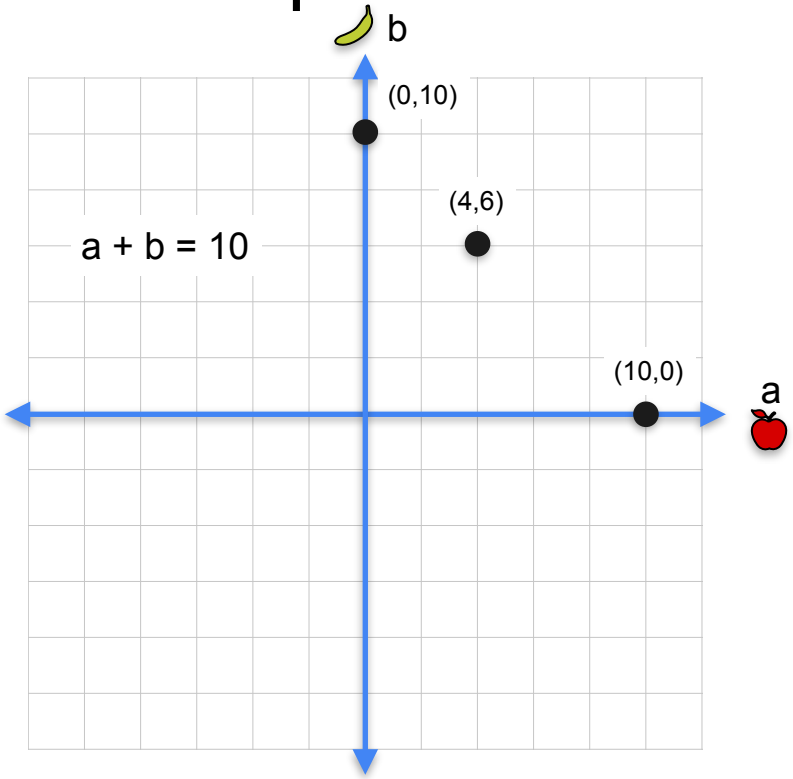

Linear equation → line

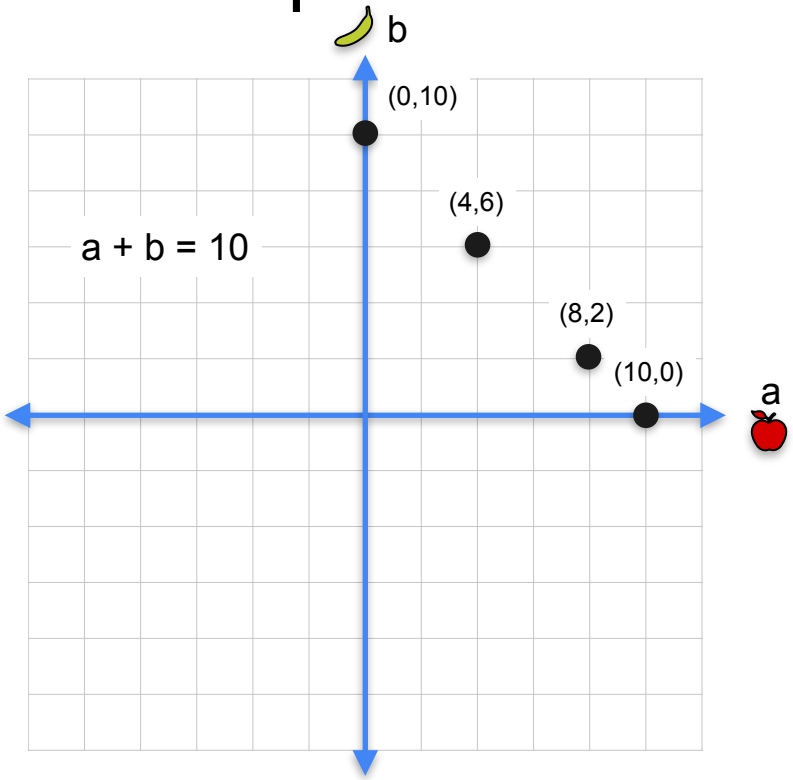

Linear equation → line

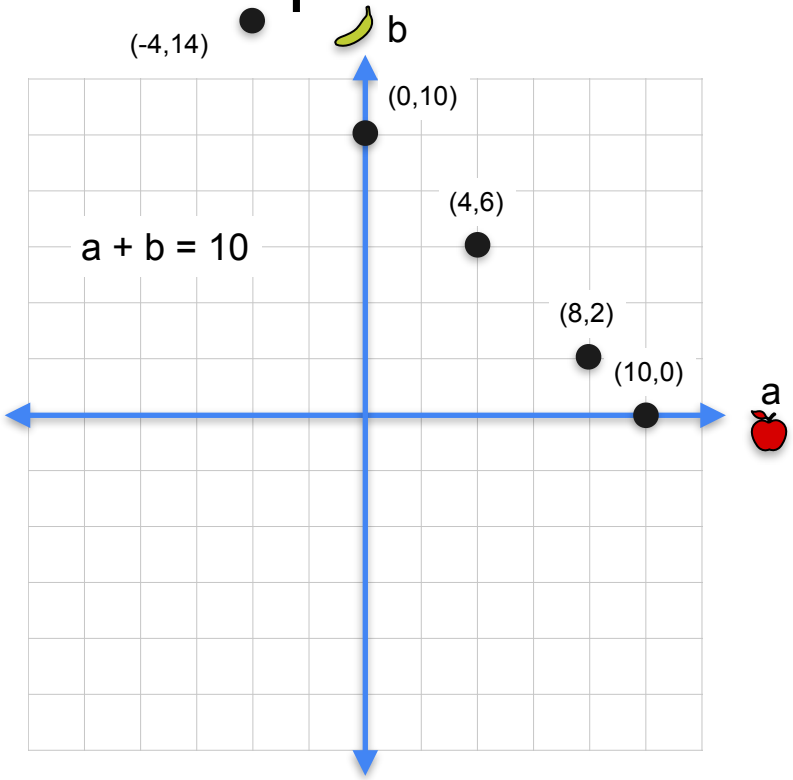

Linear equation → line

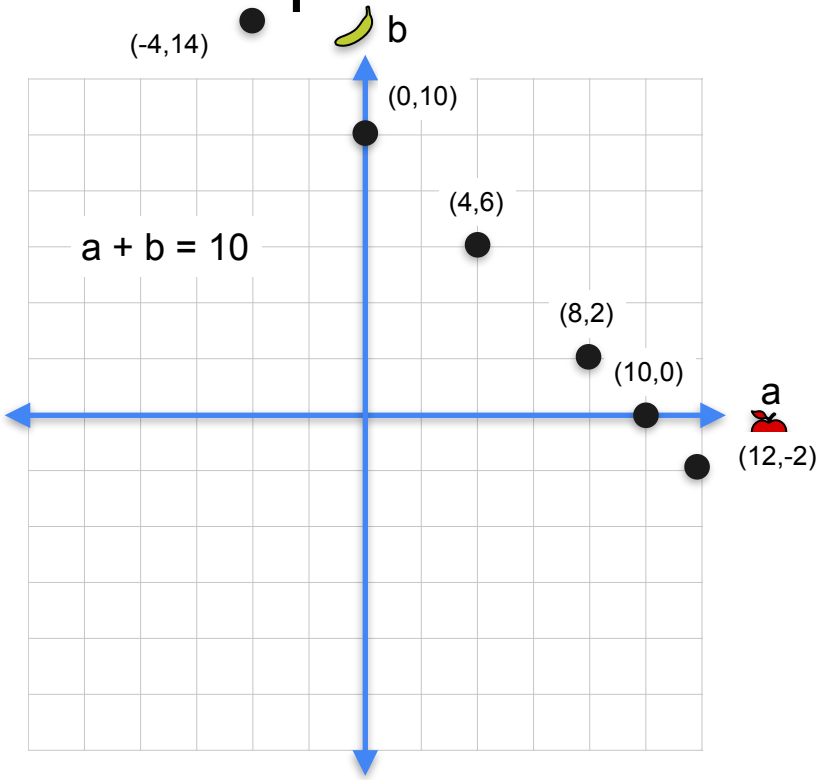

Linear equation → line

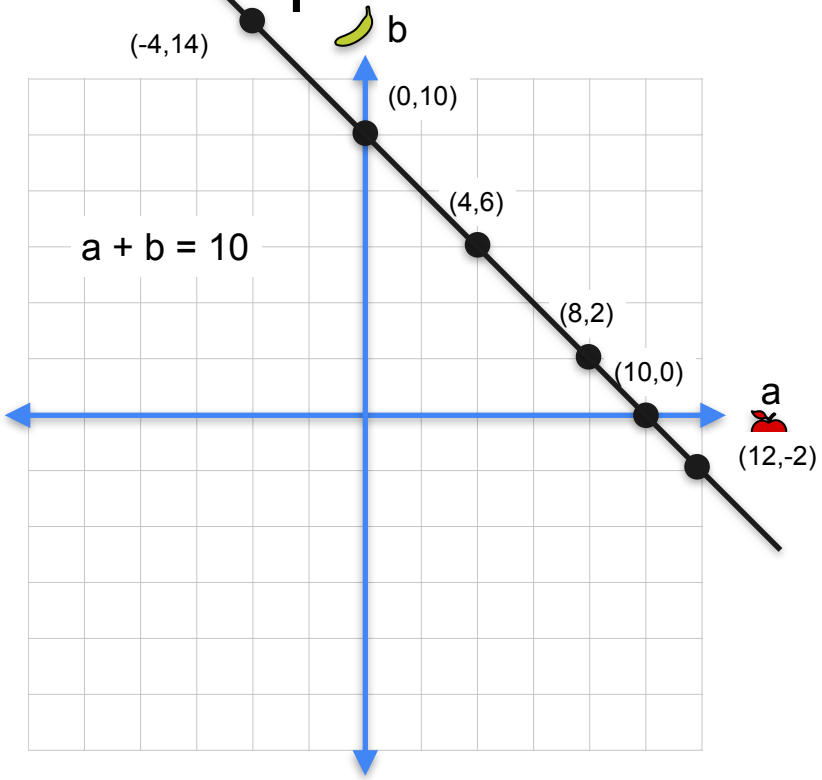

Linear equation → line

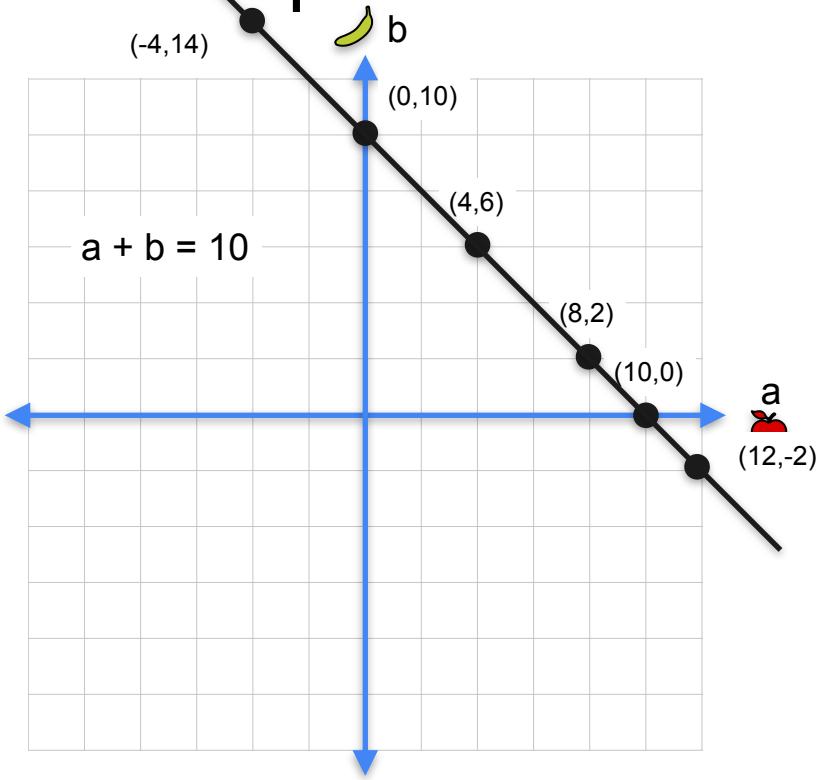

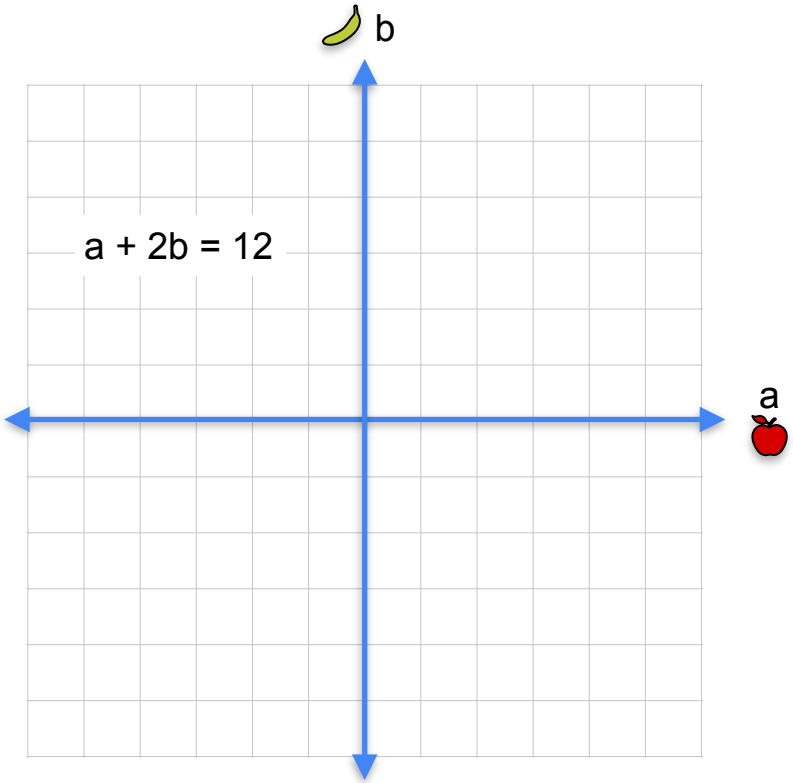

Linear equation → line

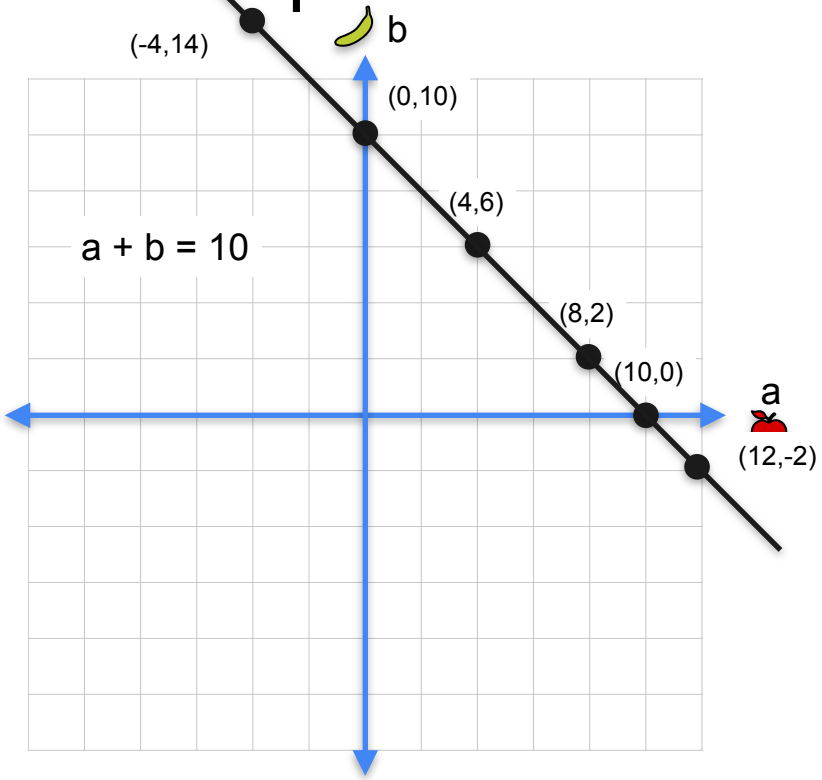

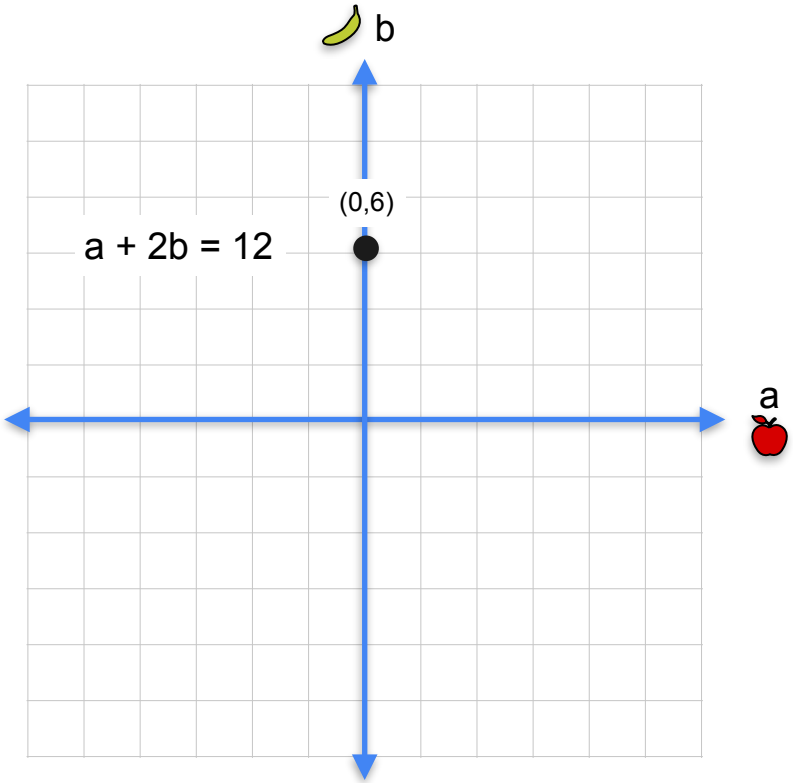

Linear equation → line

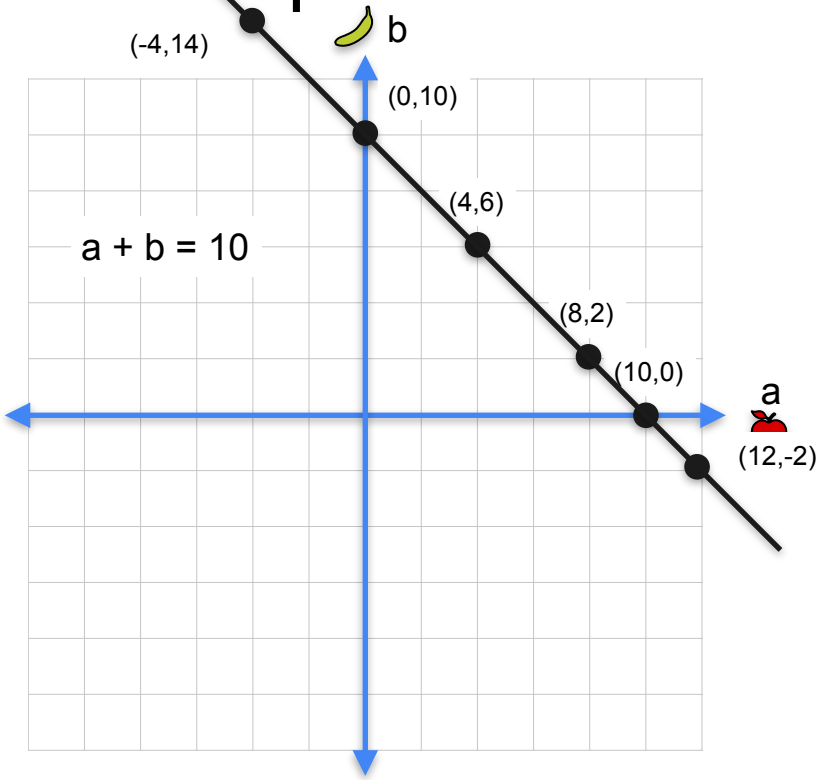

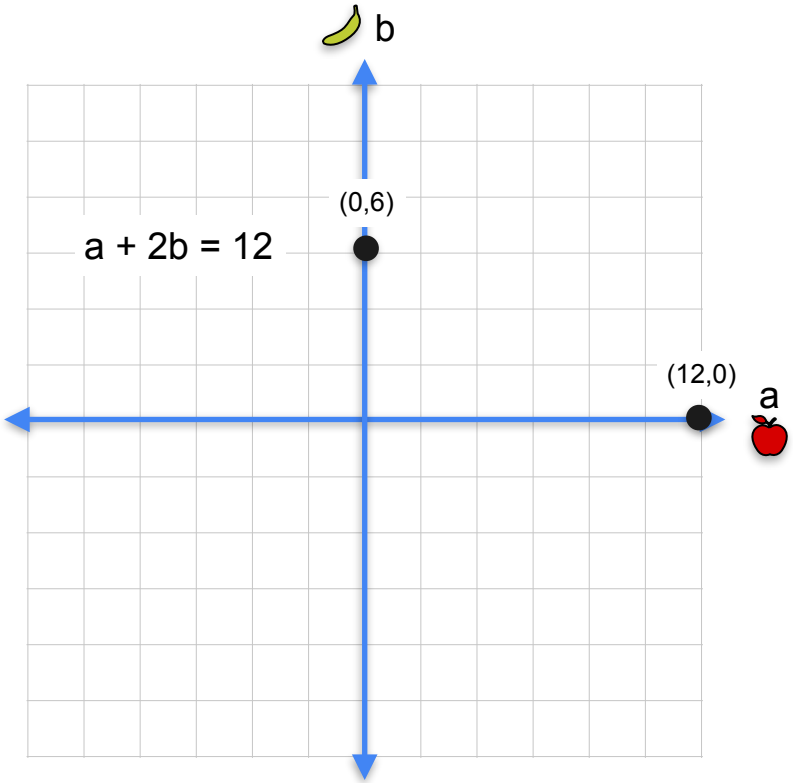

Linear equation → line

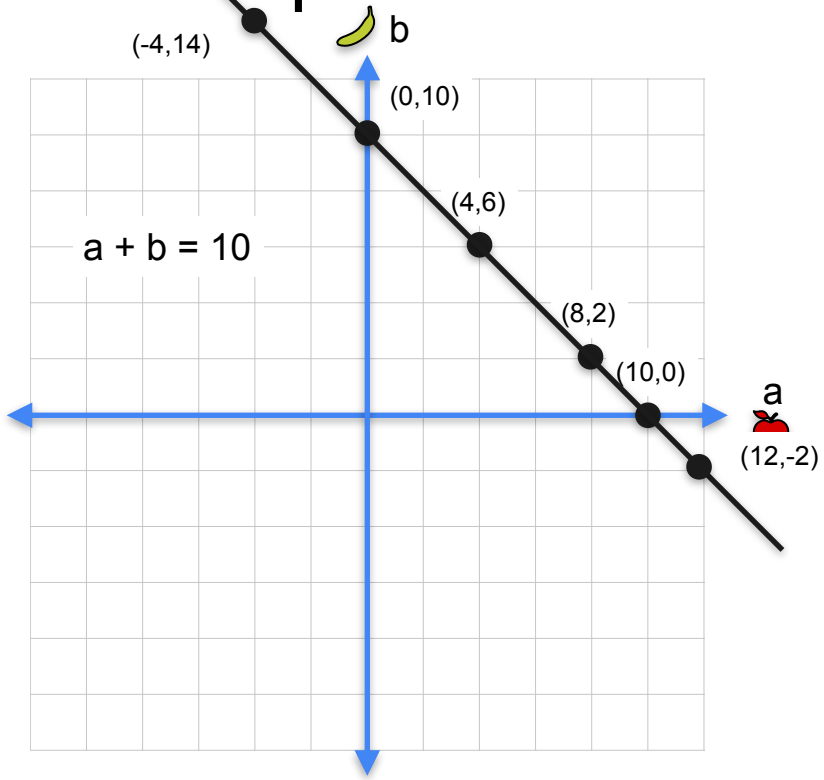

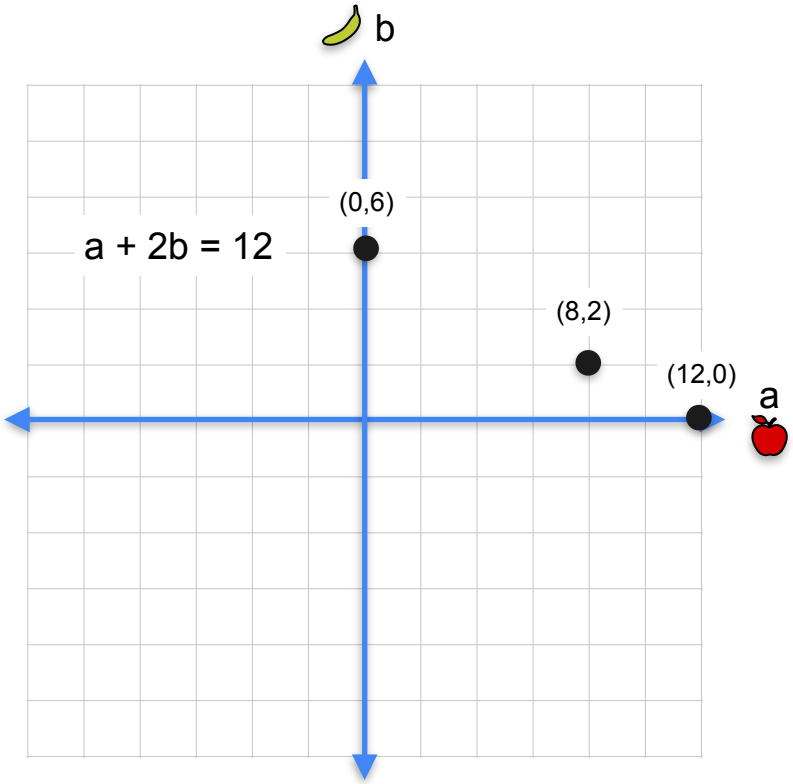

Linear equation → line

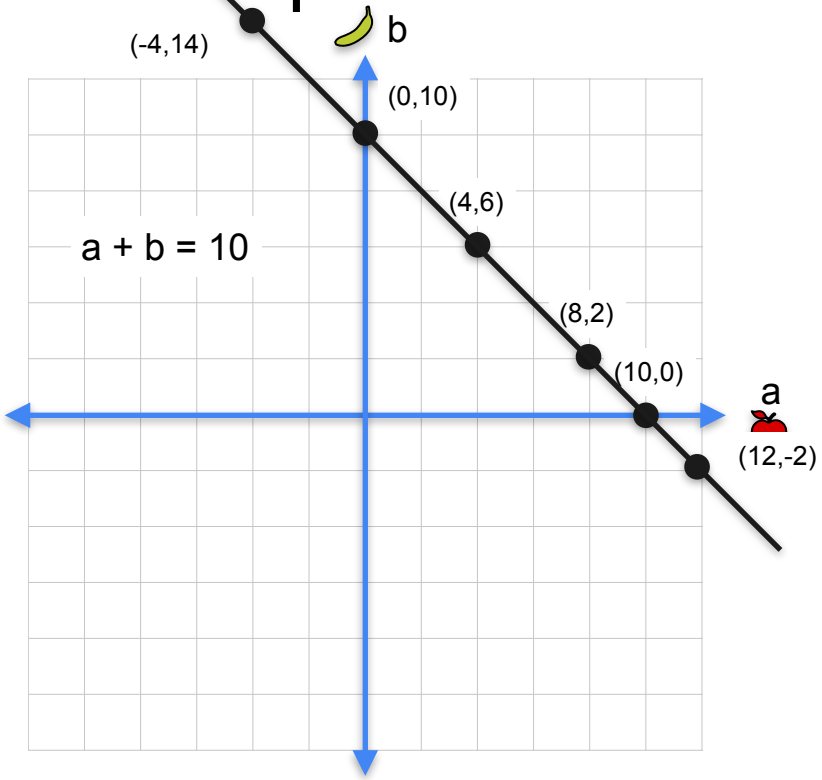

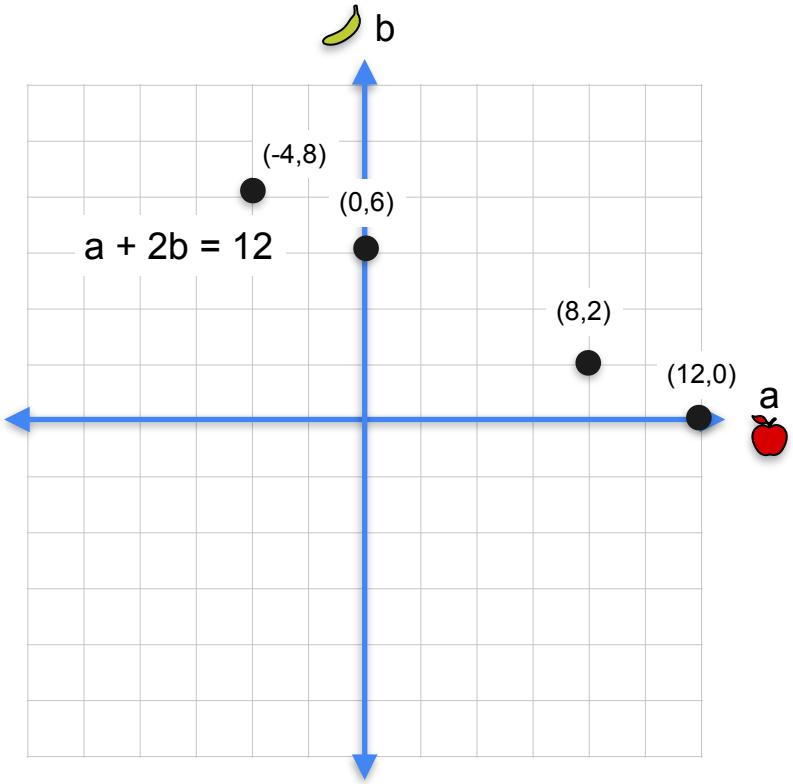

Linear equation → line

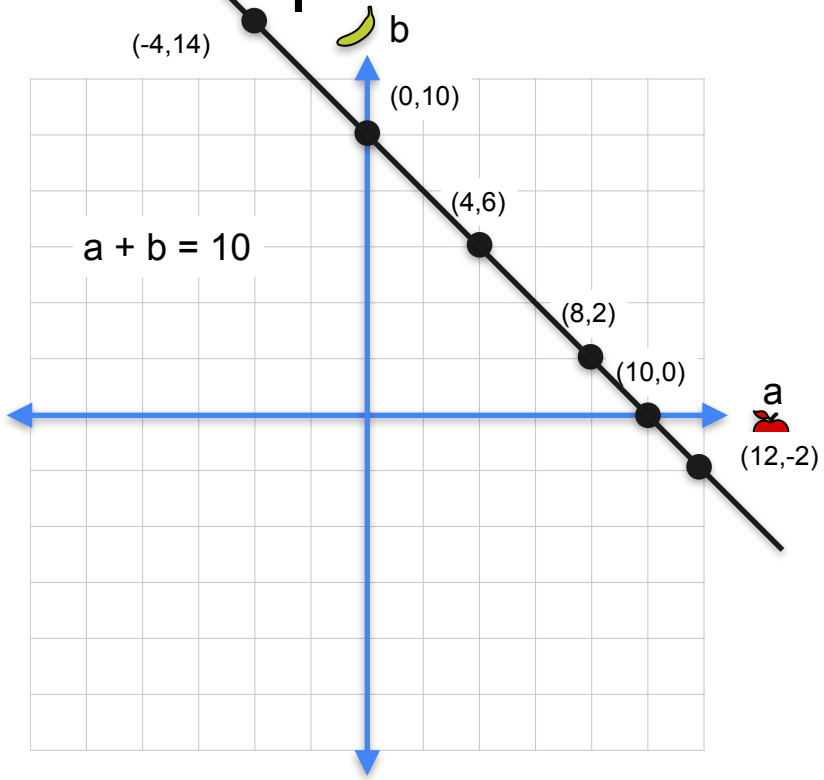

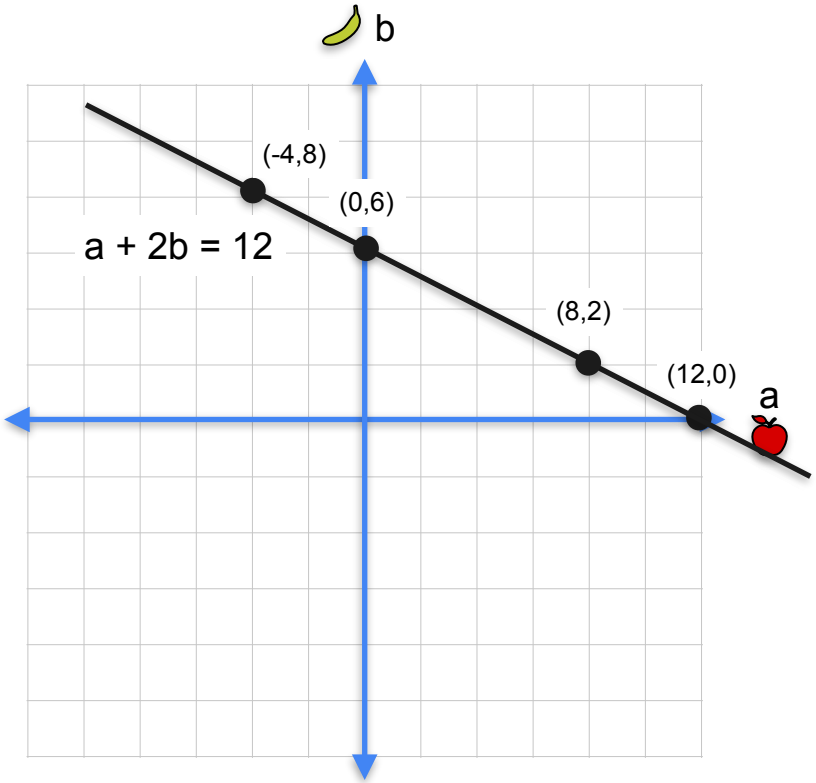

Linear equation → line

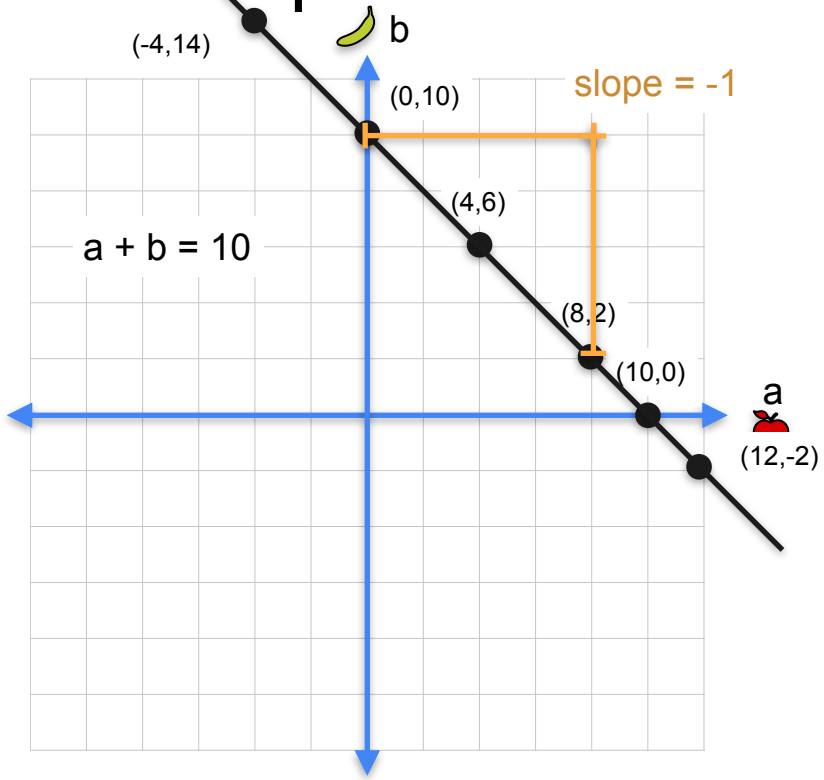

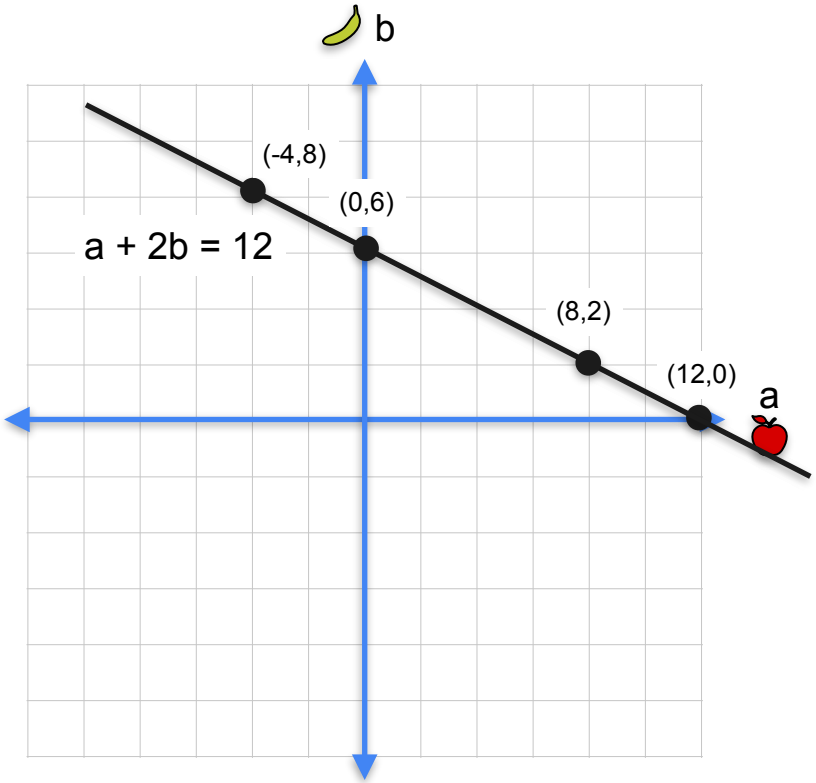

Linear equation → line

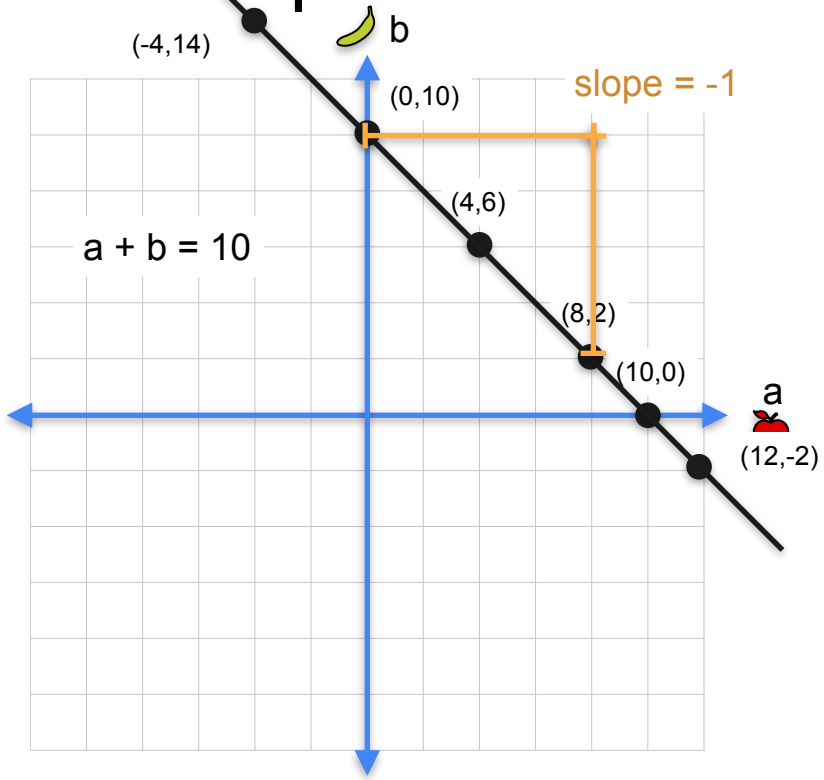

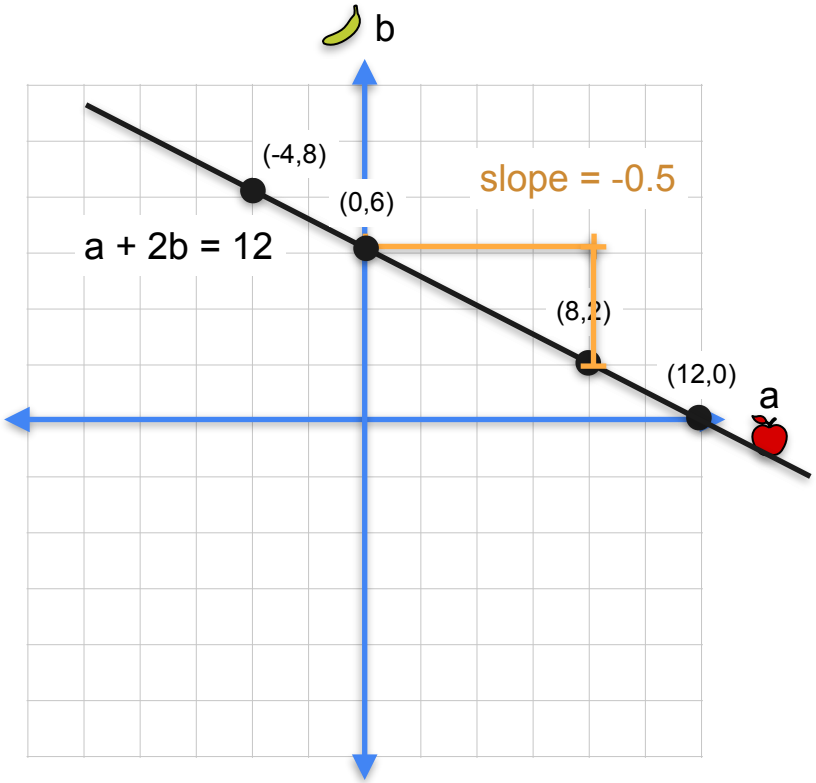

Linear equation → line

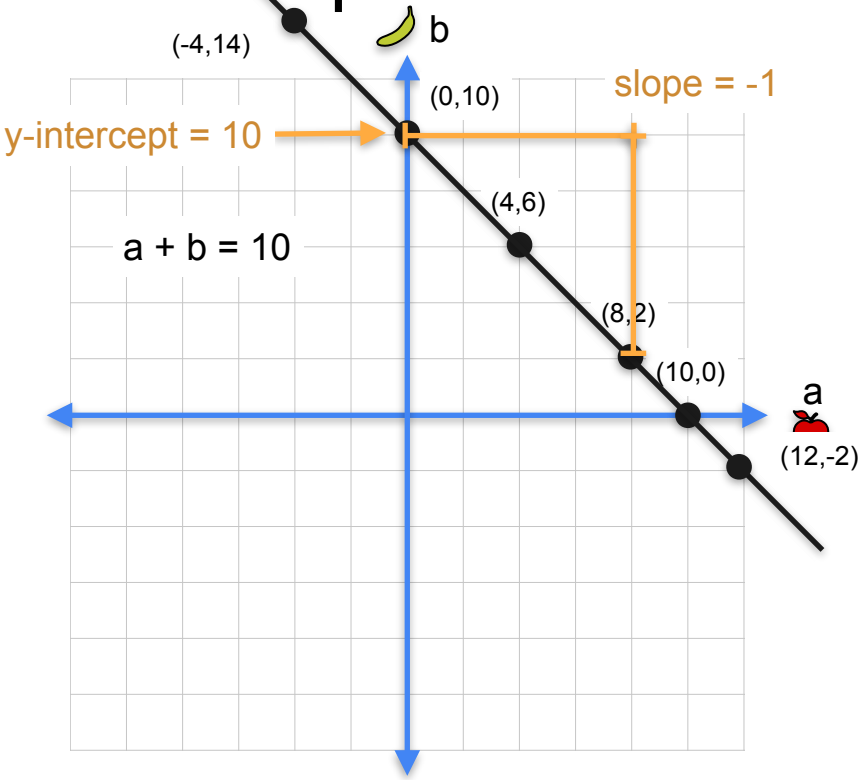

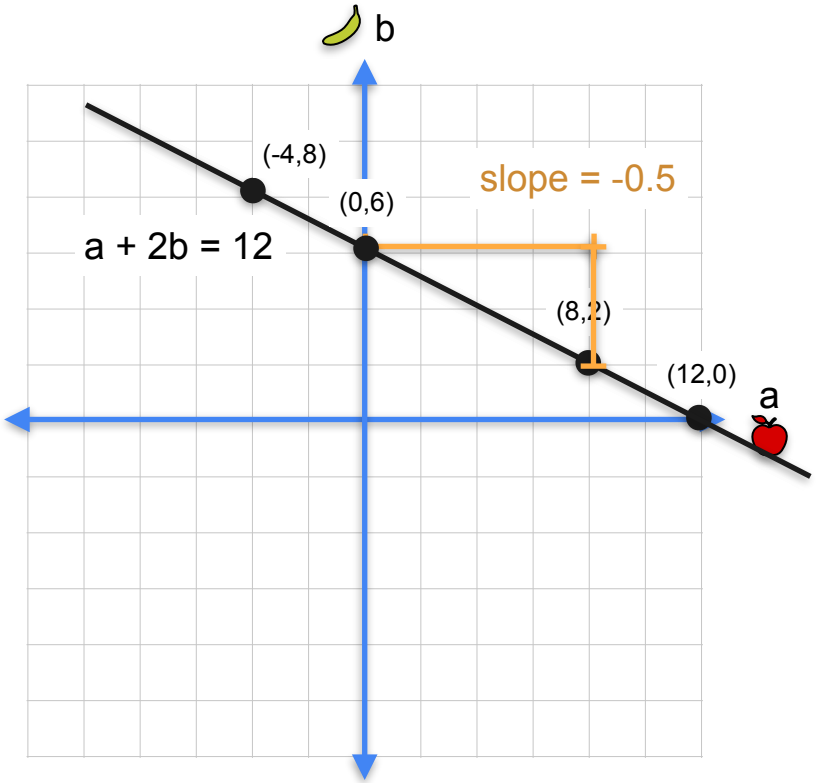

Linear equation → line

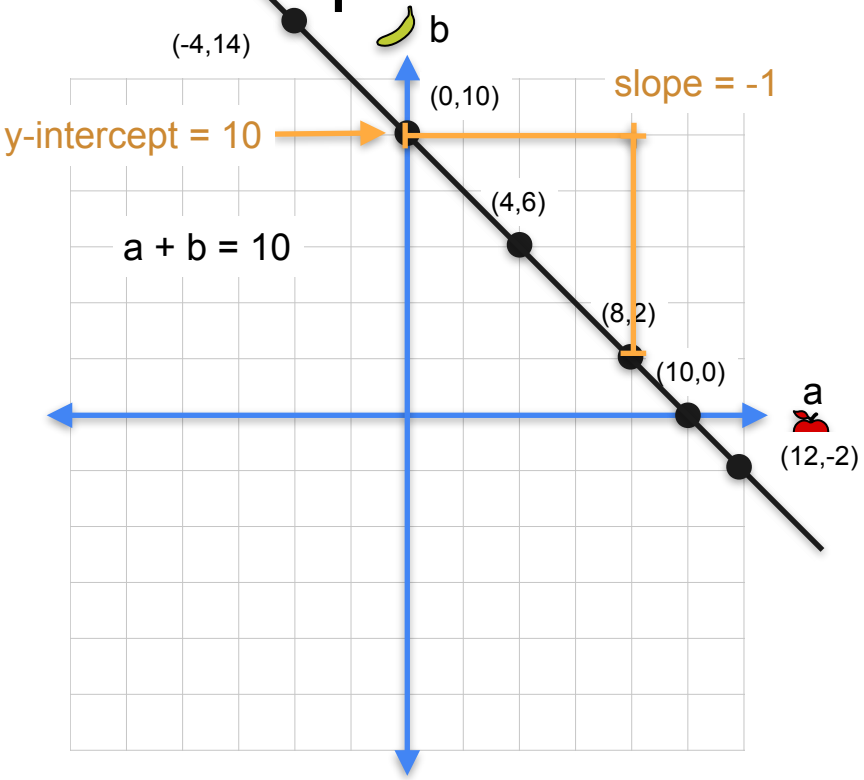

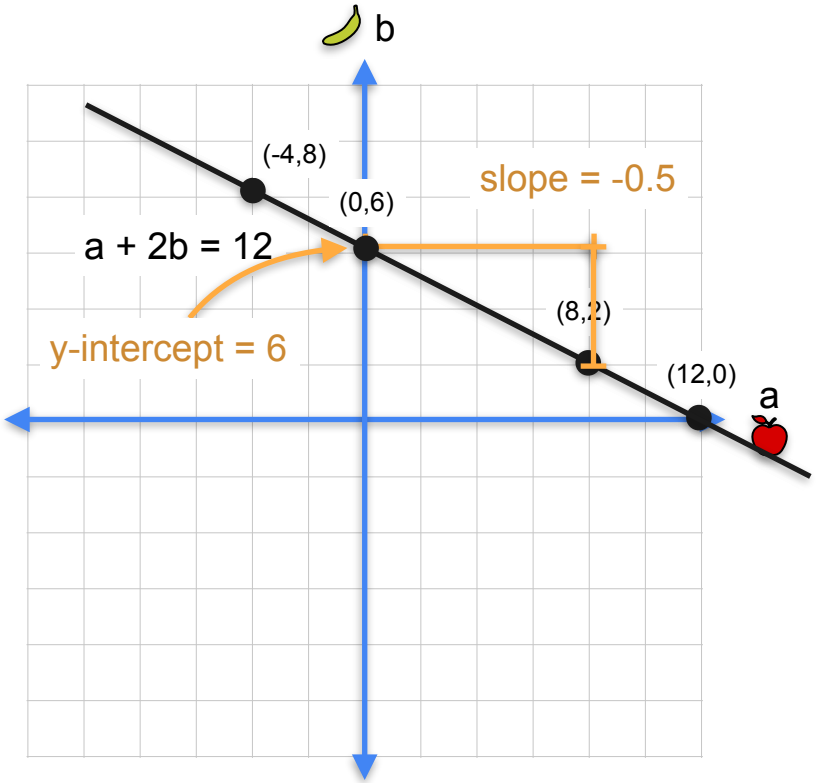

Linear equation → line

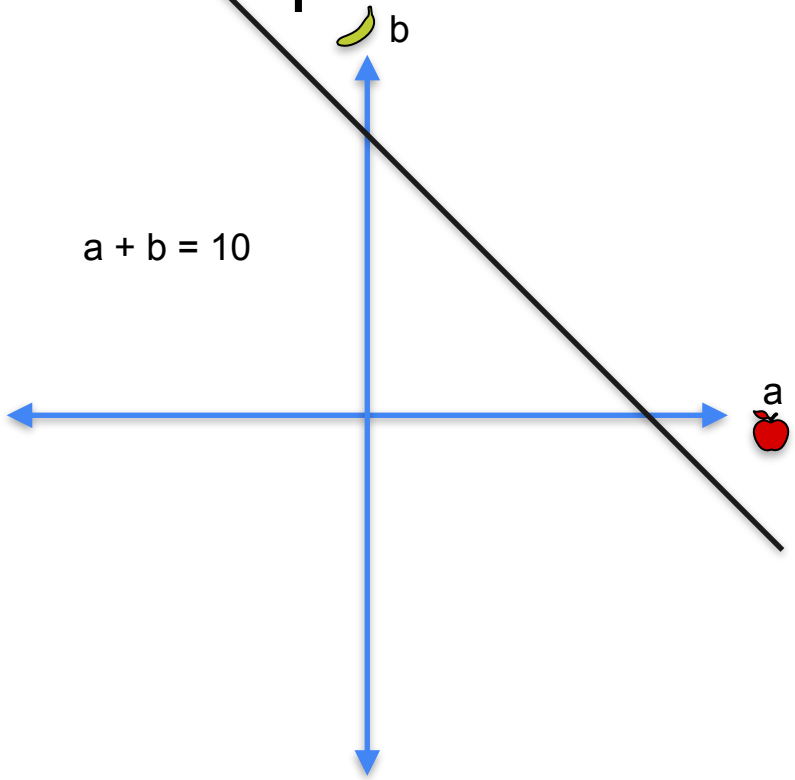

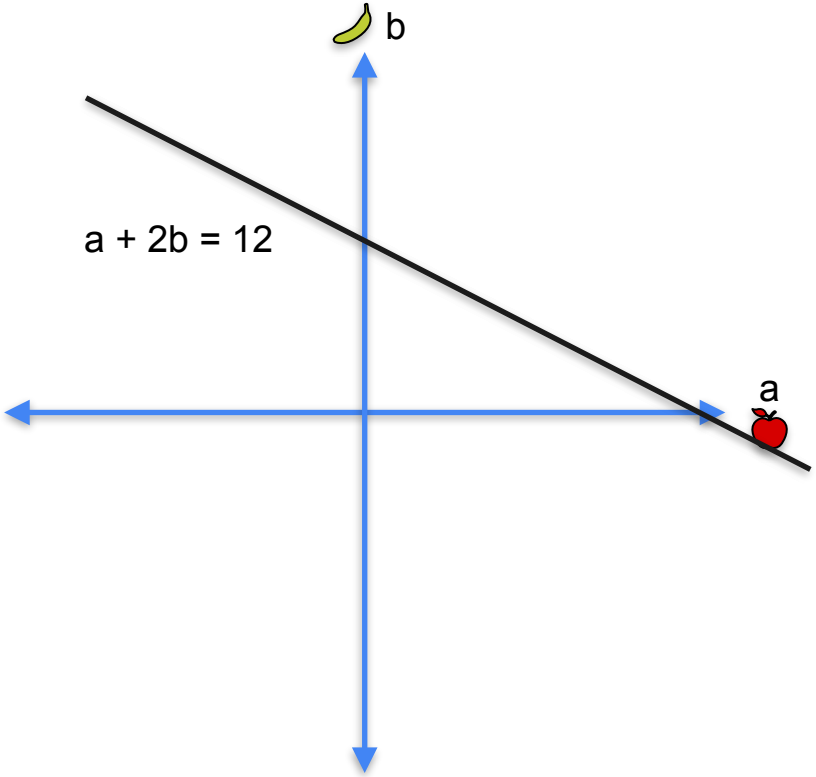

Linear equation → line

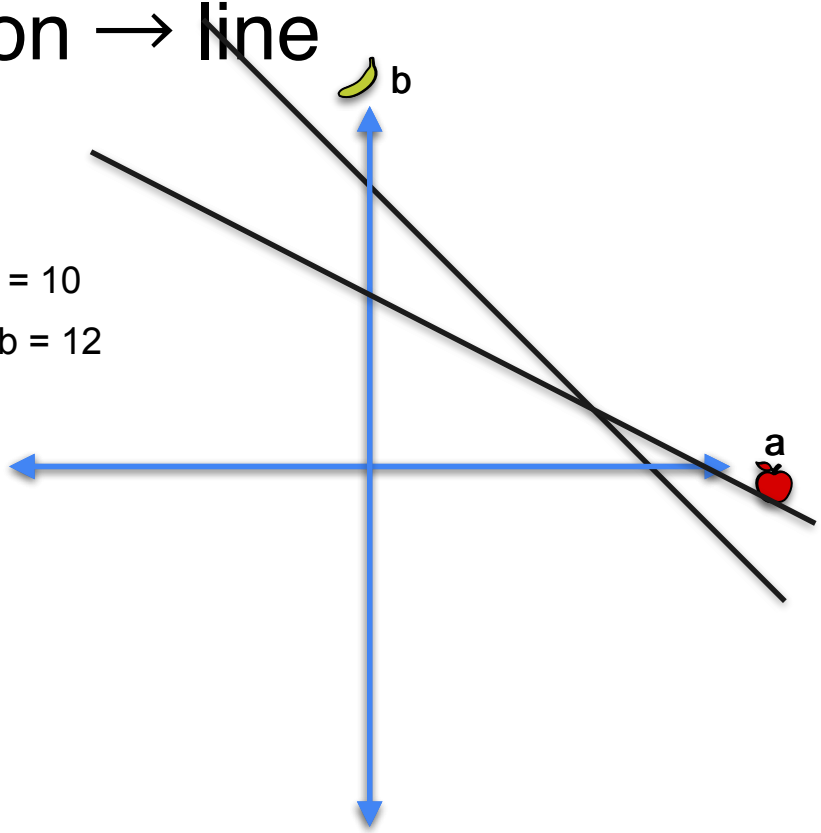

$a + b = 10$

$a + 2b = 12$

Linear equation → line

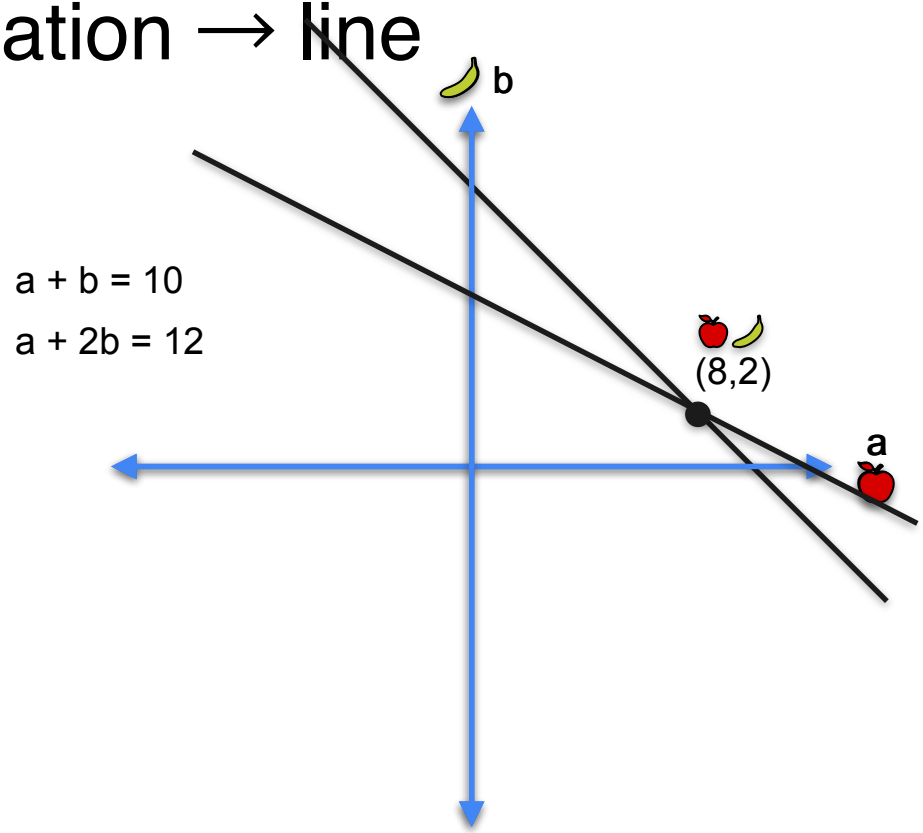

Linear equation → line

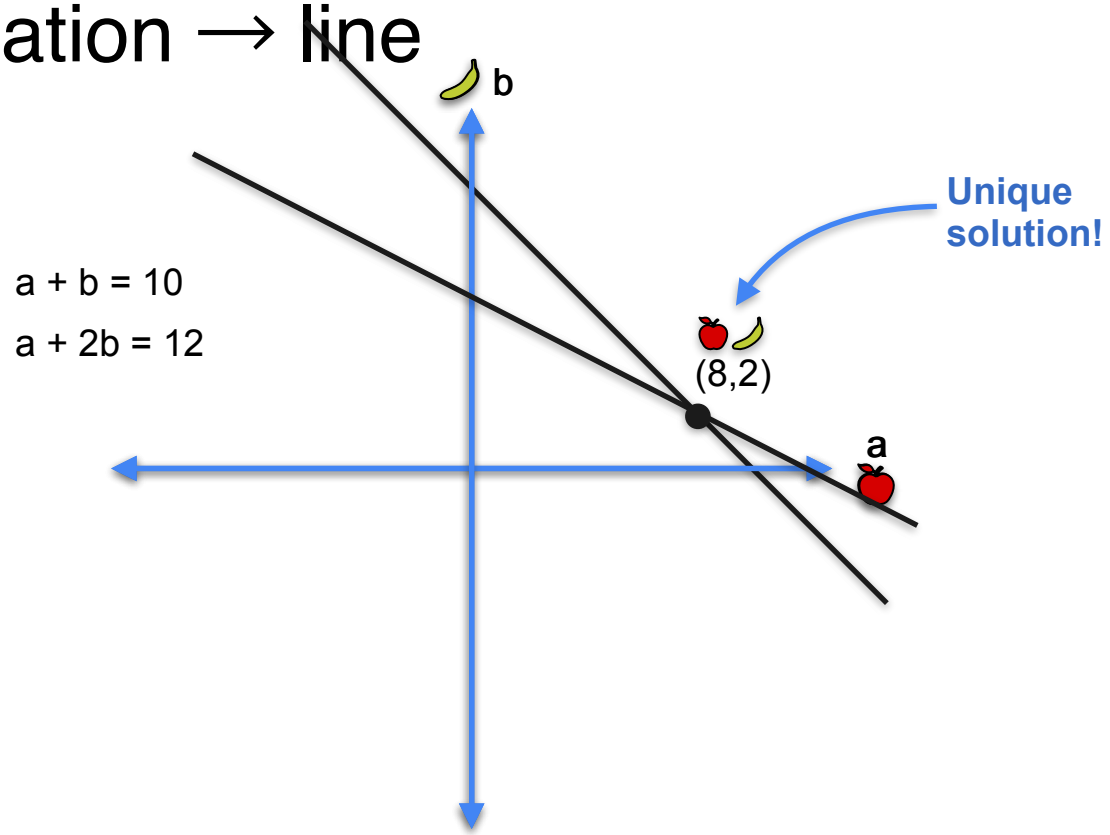

Linear equation → line

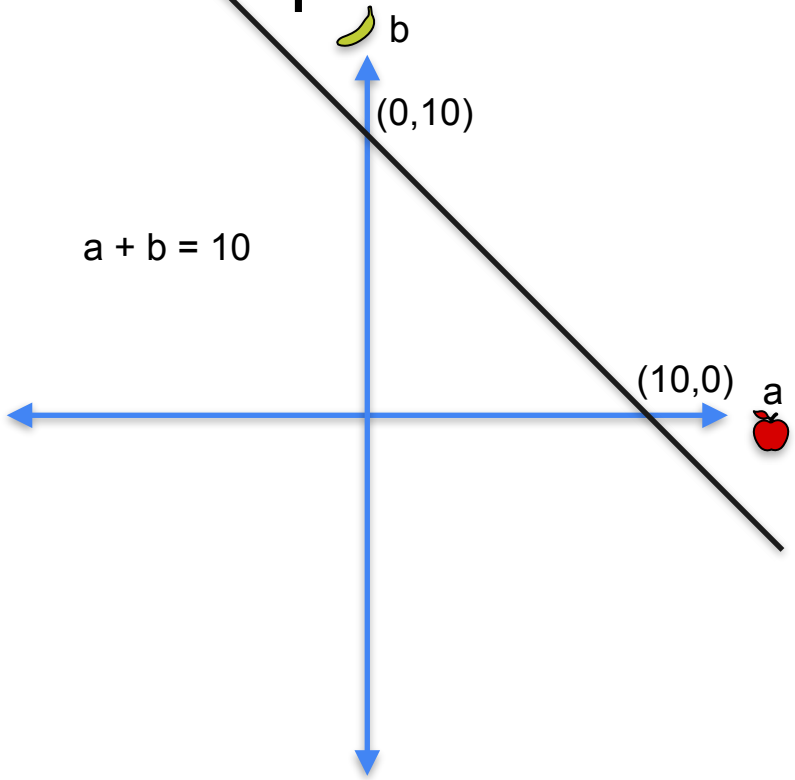

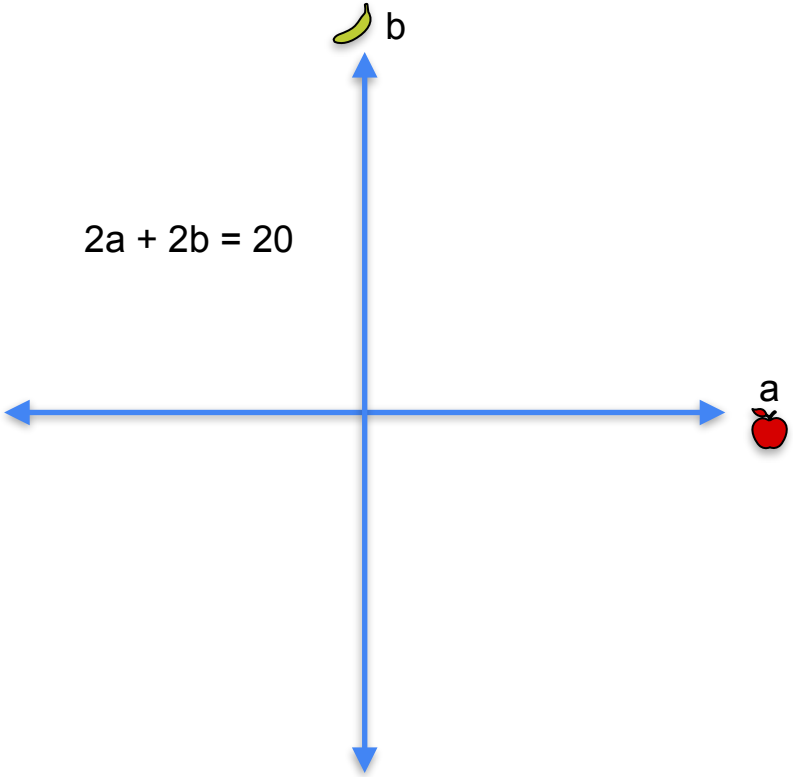

Linear equation → line

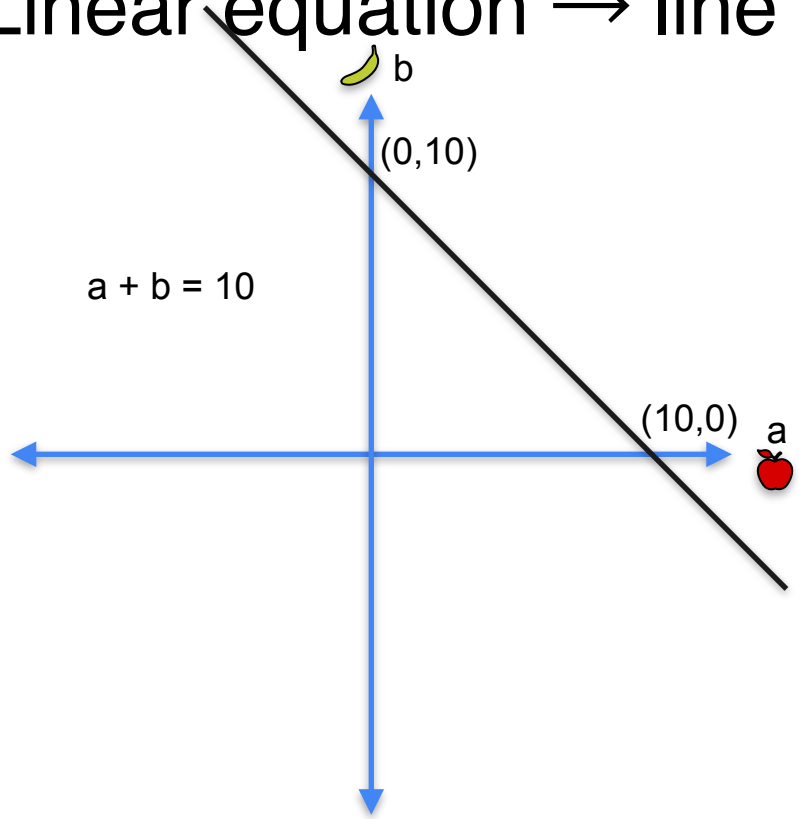

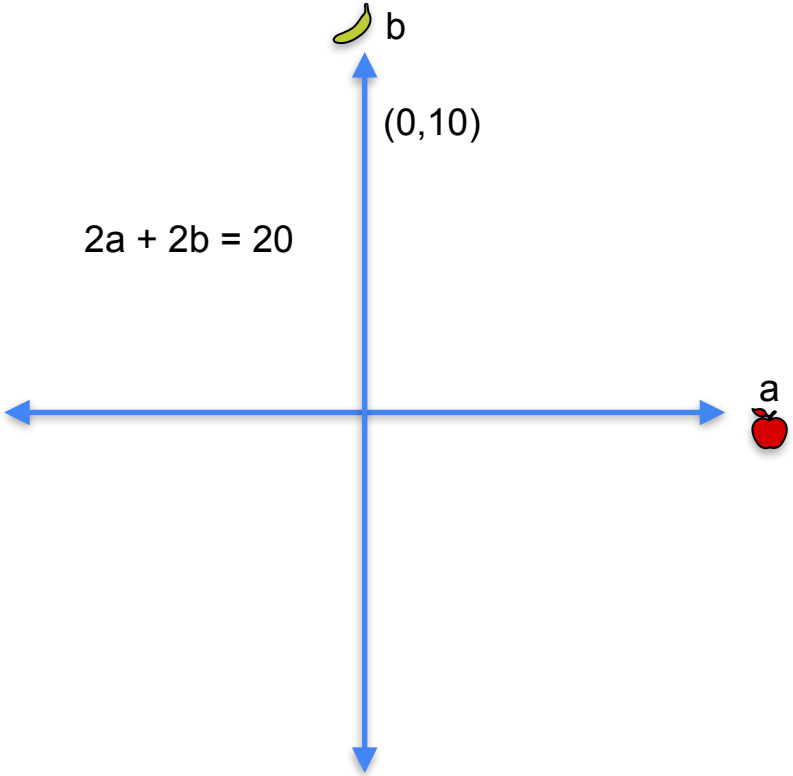

Linear equation → line

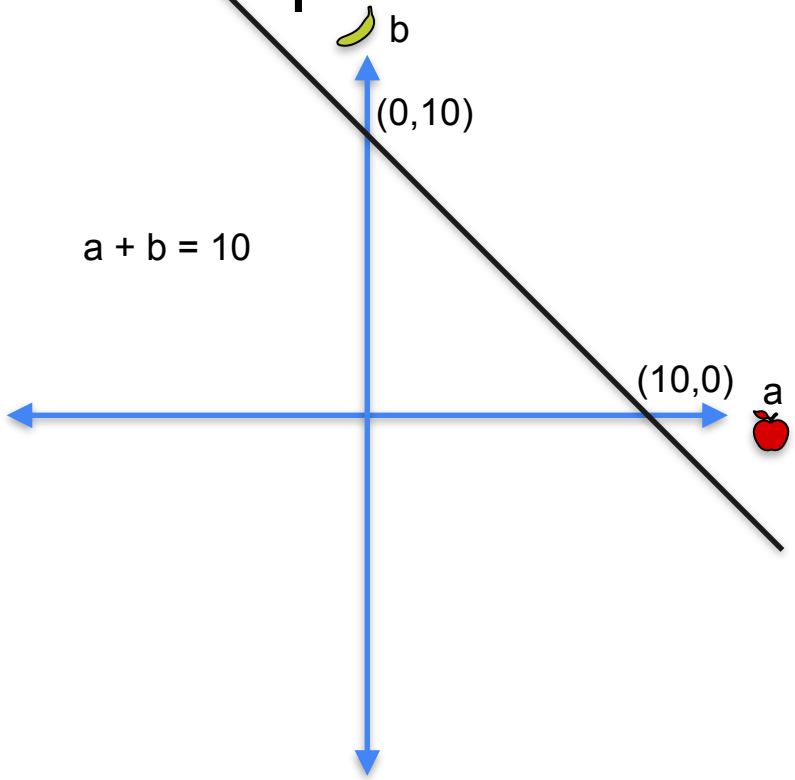

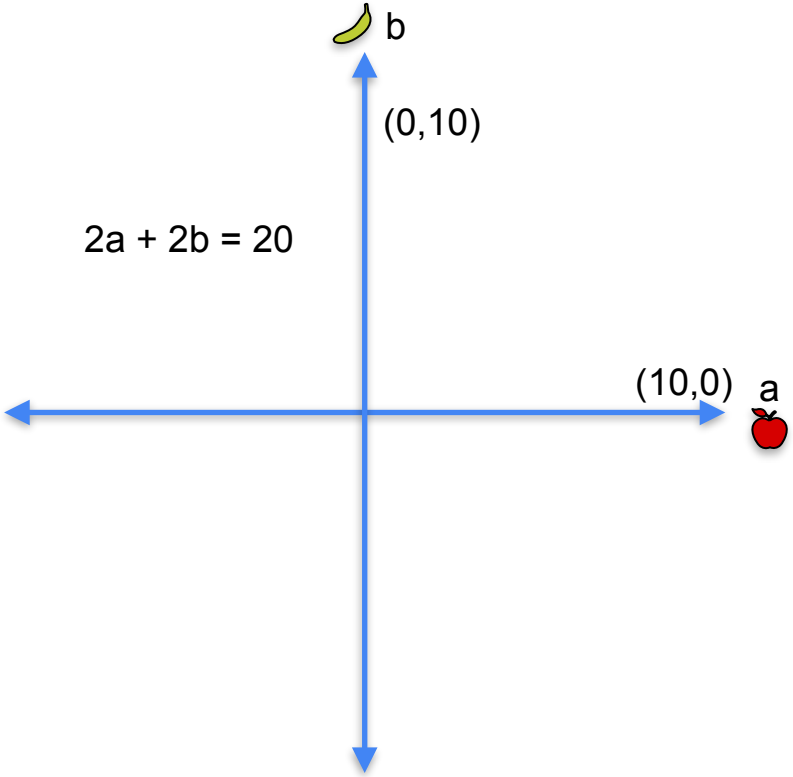

Linear equation → line

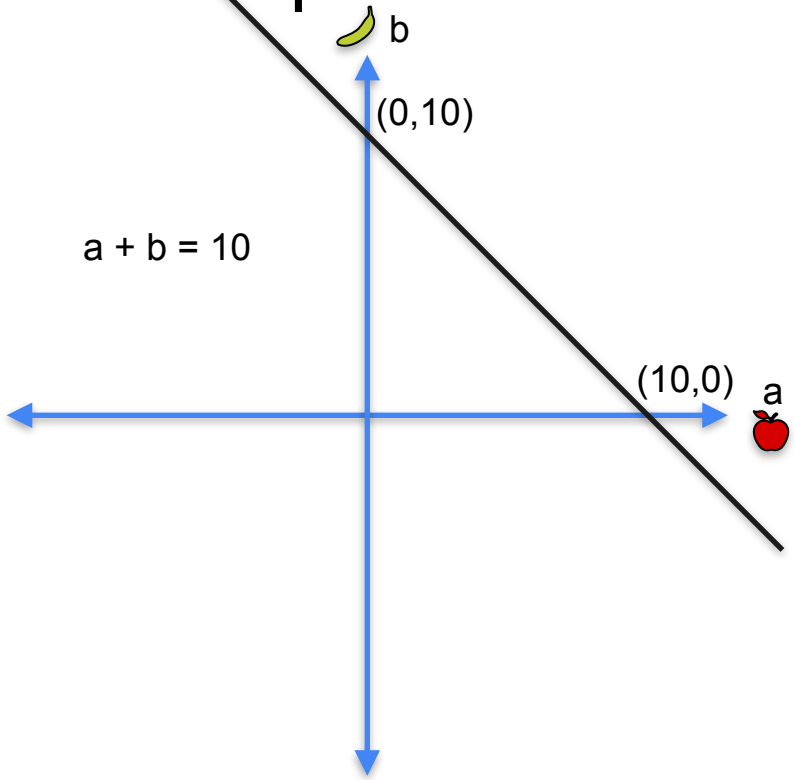

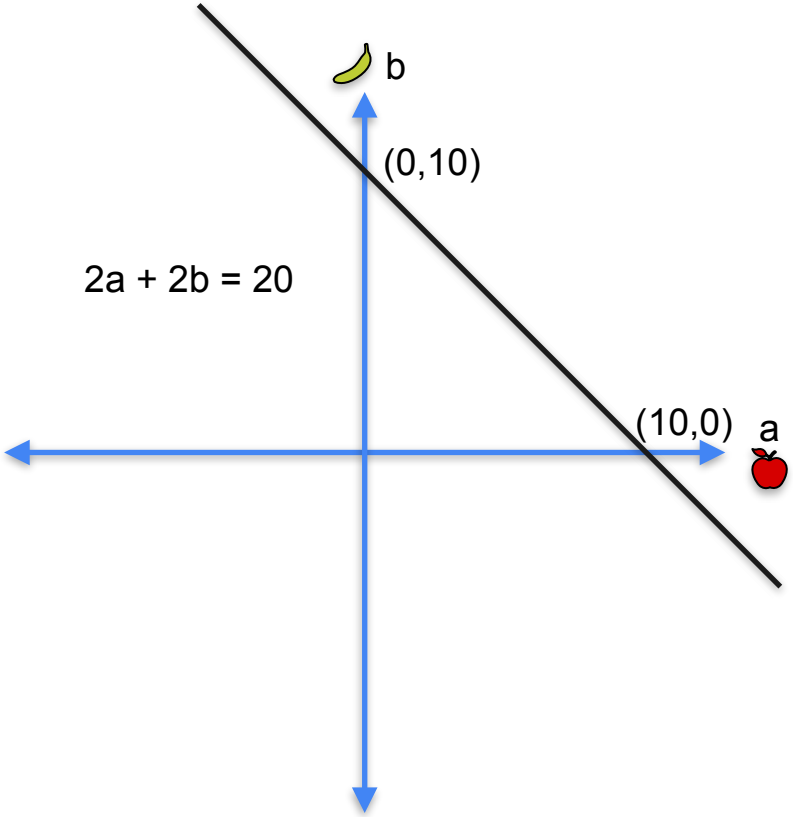

Linear equation → line

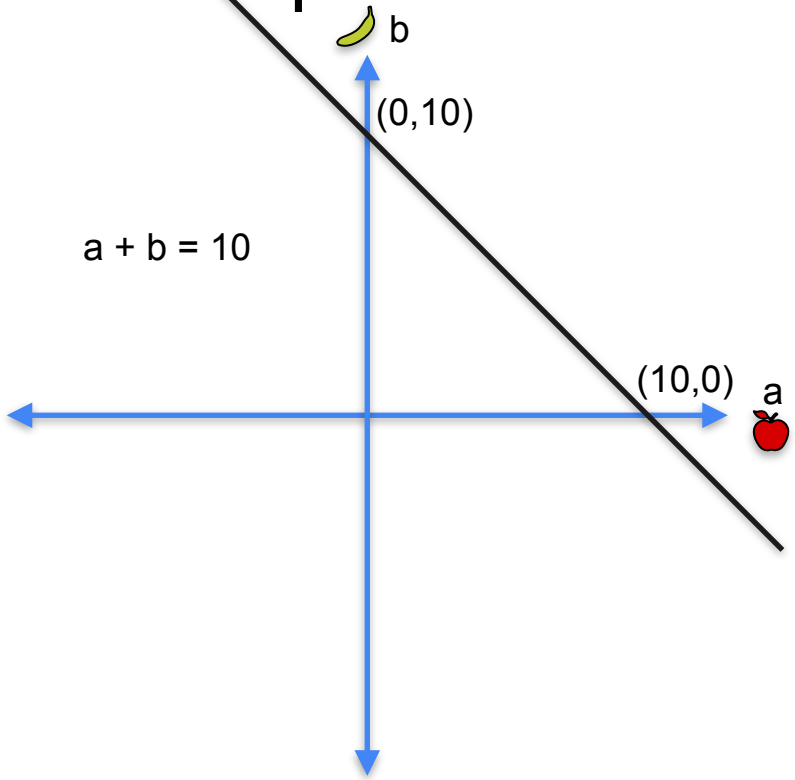

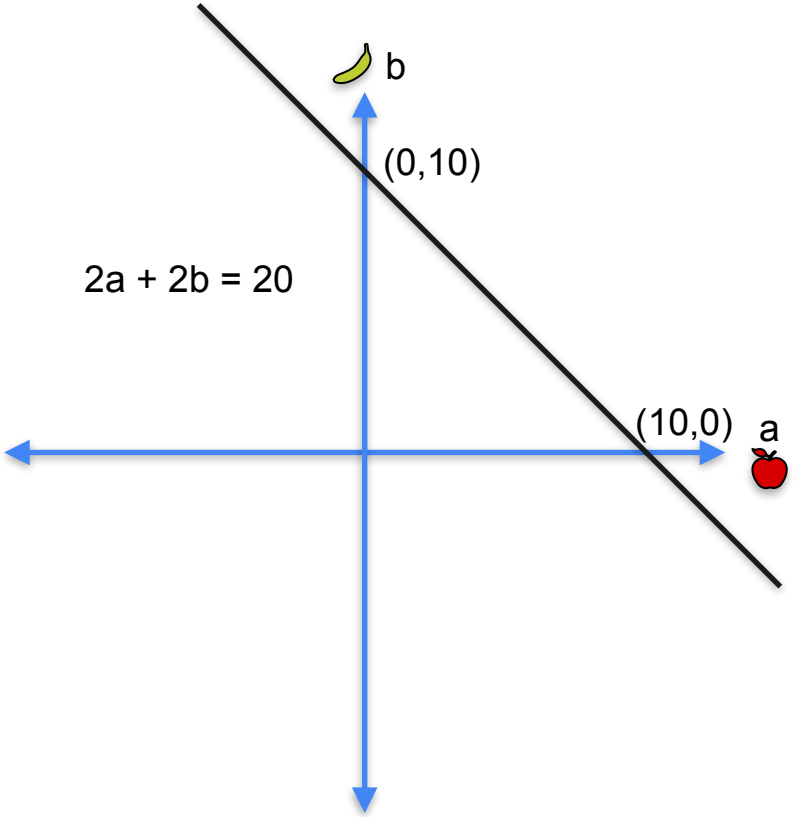

Linear equation → line

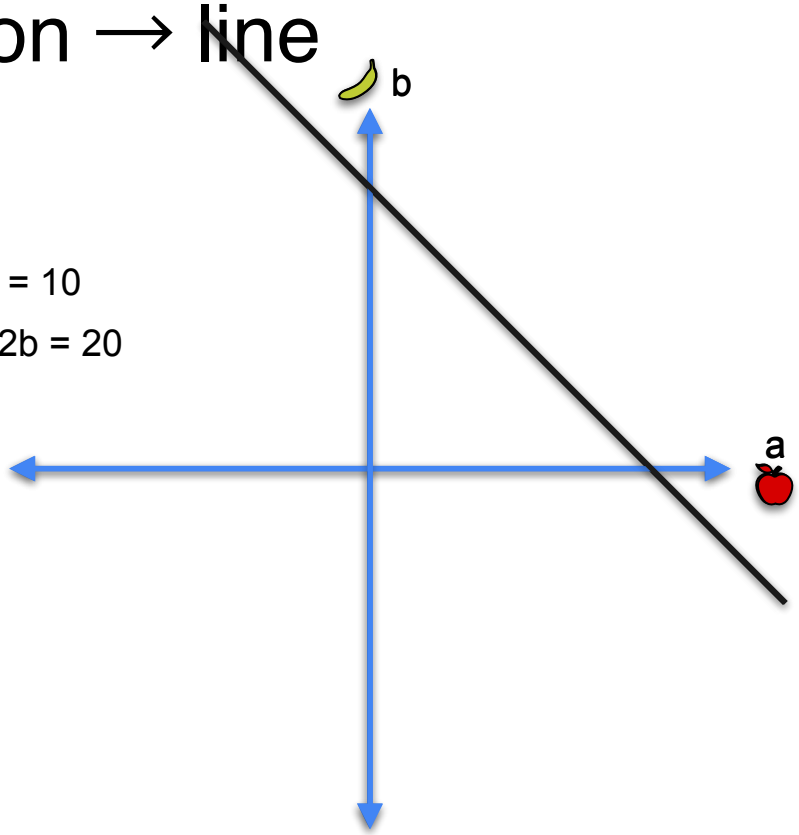

$a + b = 10$

$2a + 2b = 20$

Linear equation → line

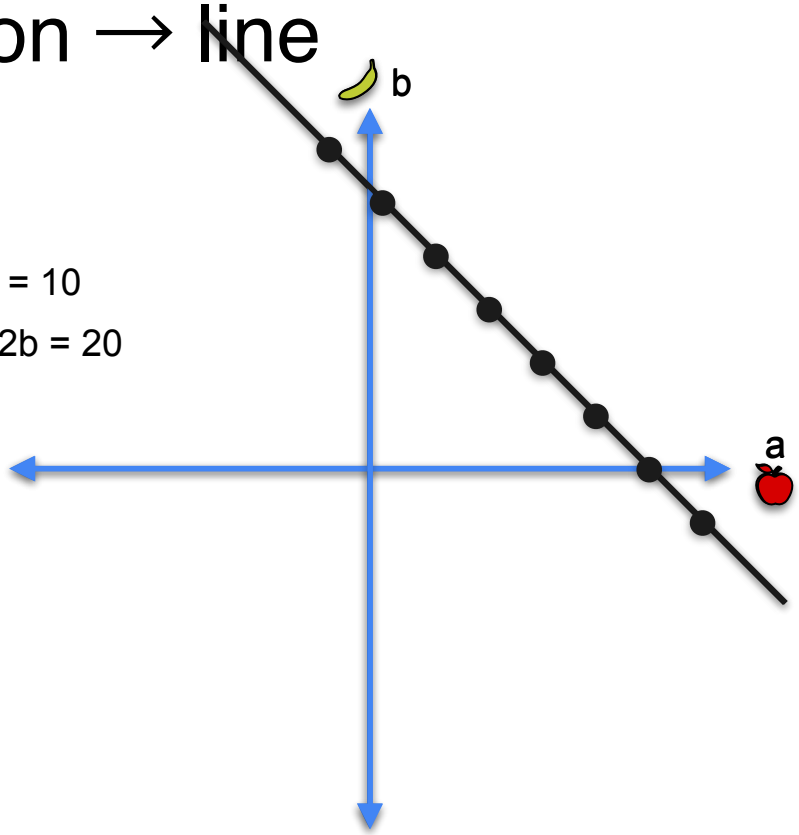

$a + b = 10$

$2a + 2b = 20$

Linear equation → line

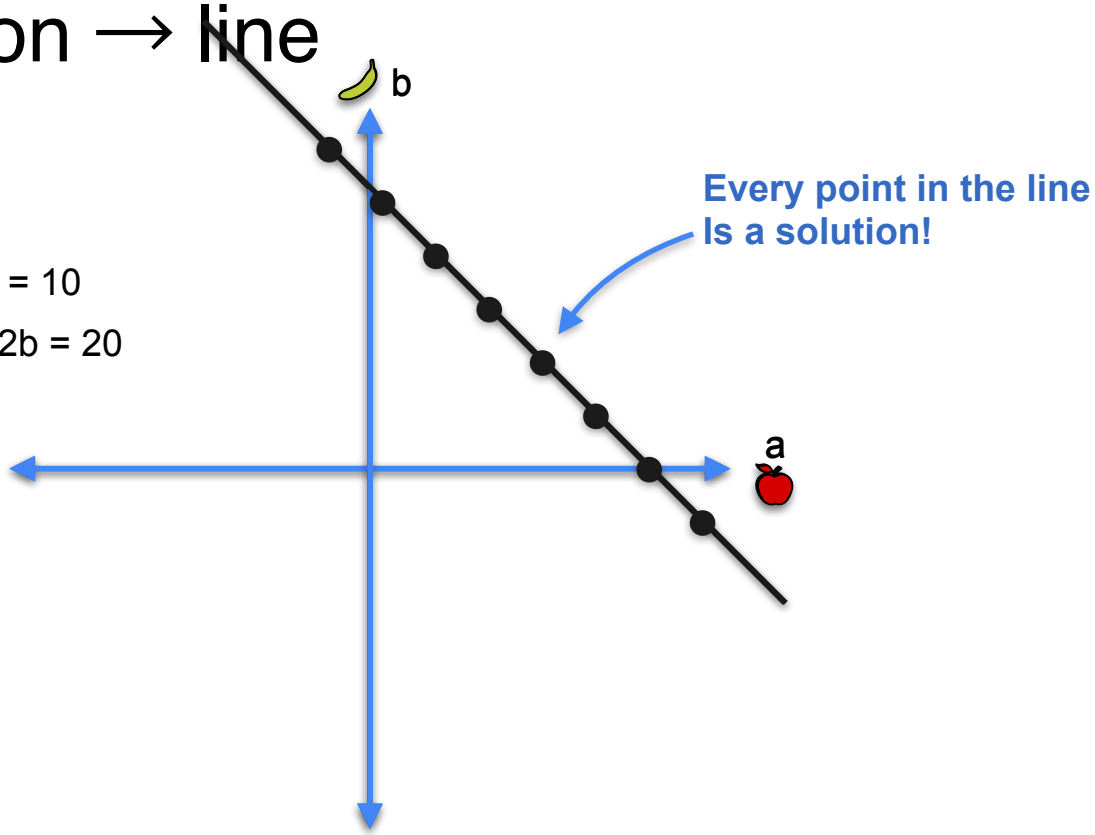

$a + b = 10$

$2a + 2b = 20$

Linear equation → line

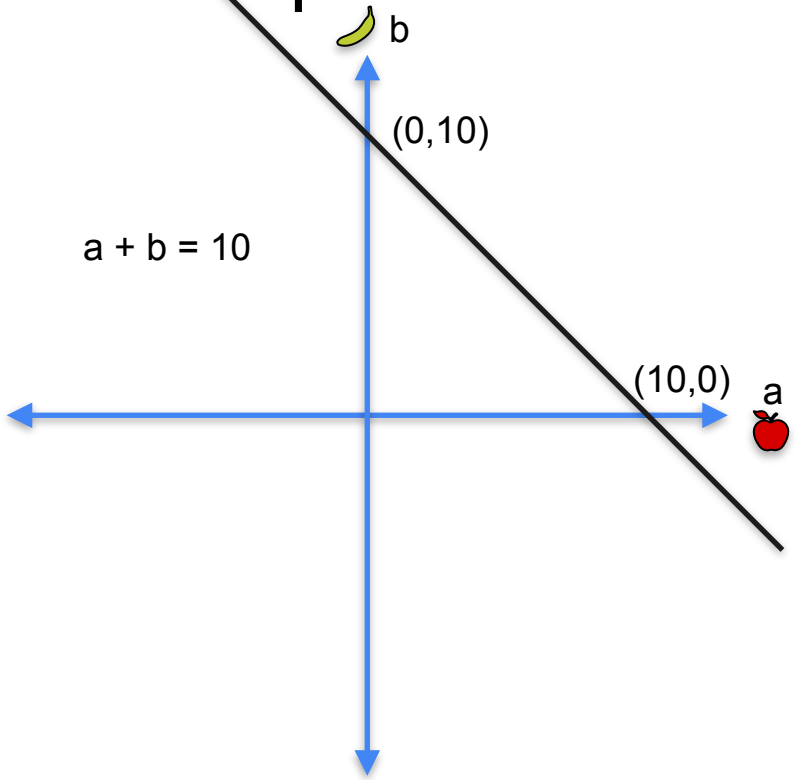

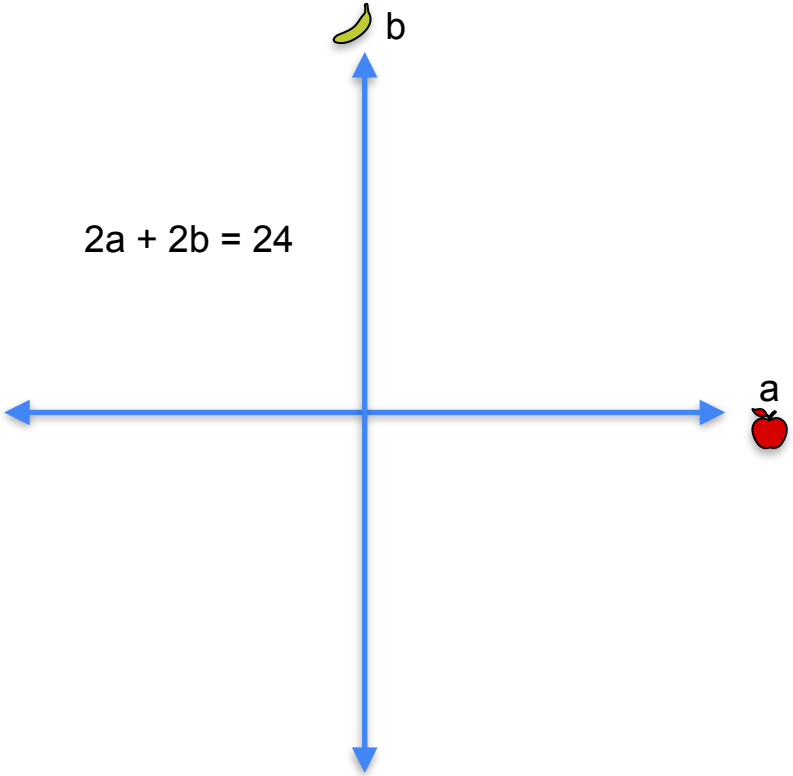

Linear equation → line

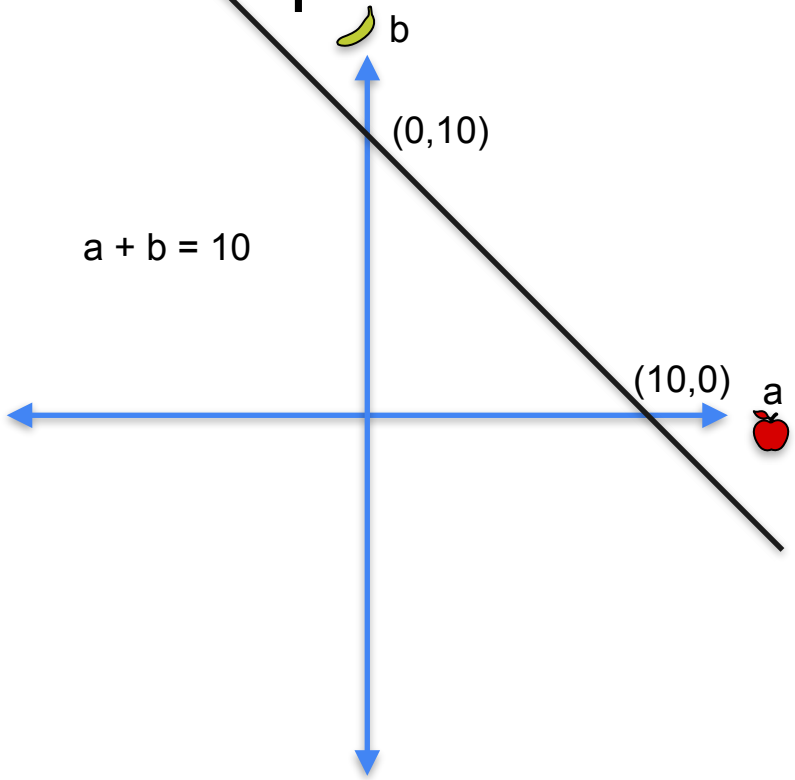

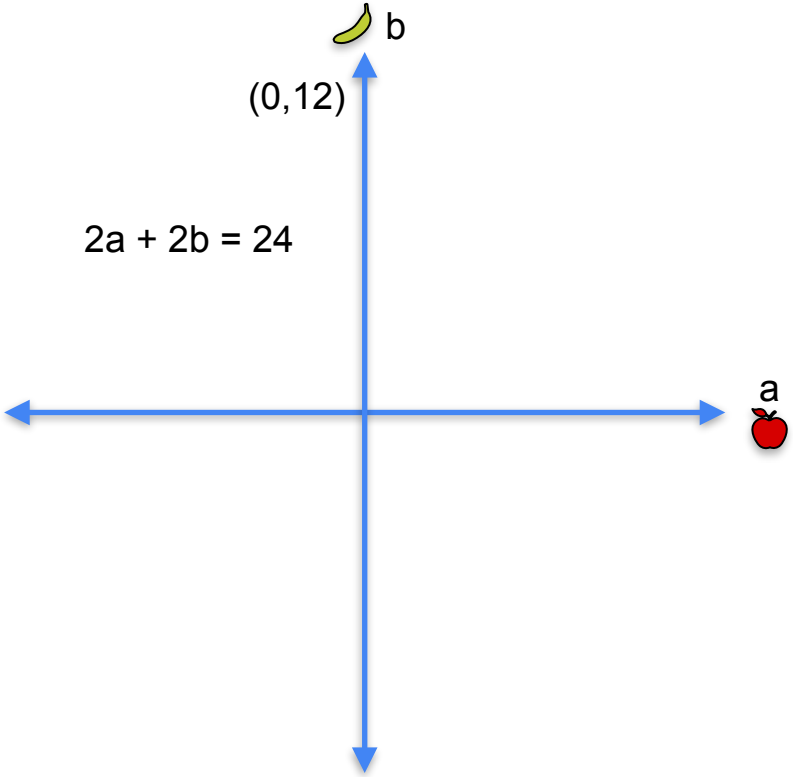

Linear equation → line

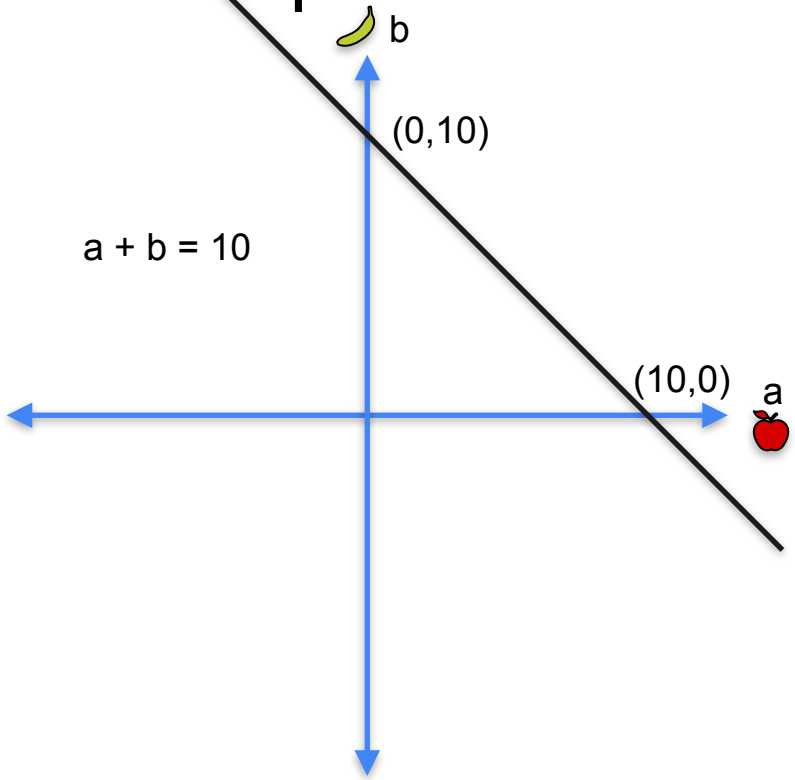

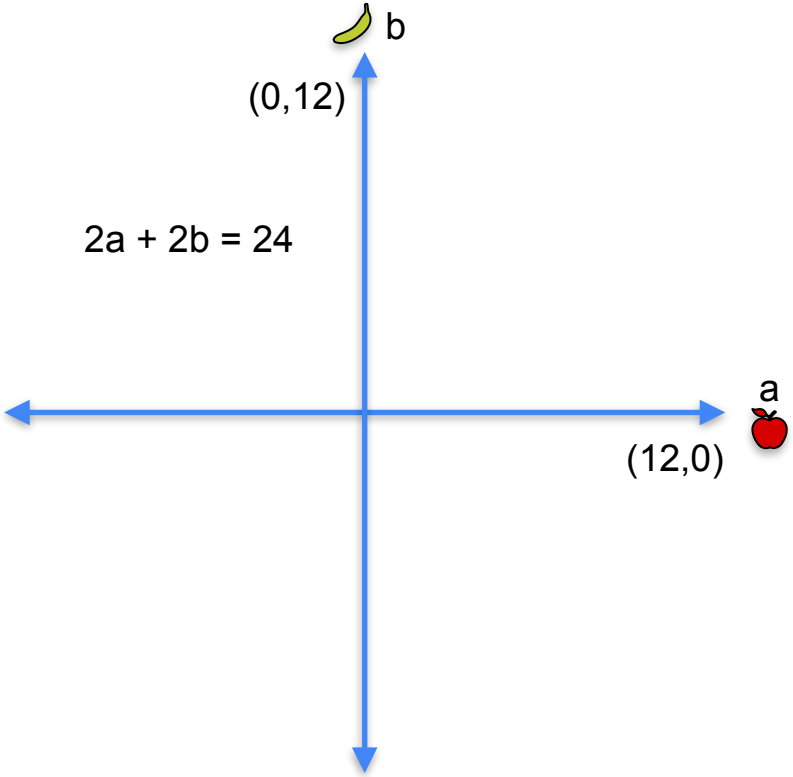

Linear equation → line

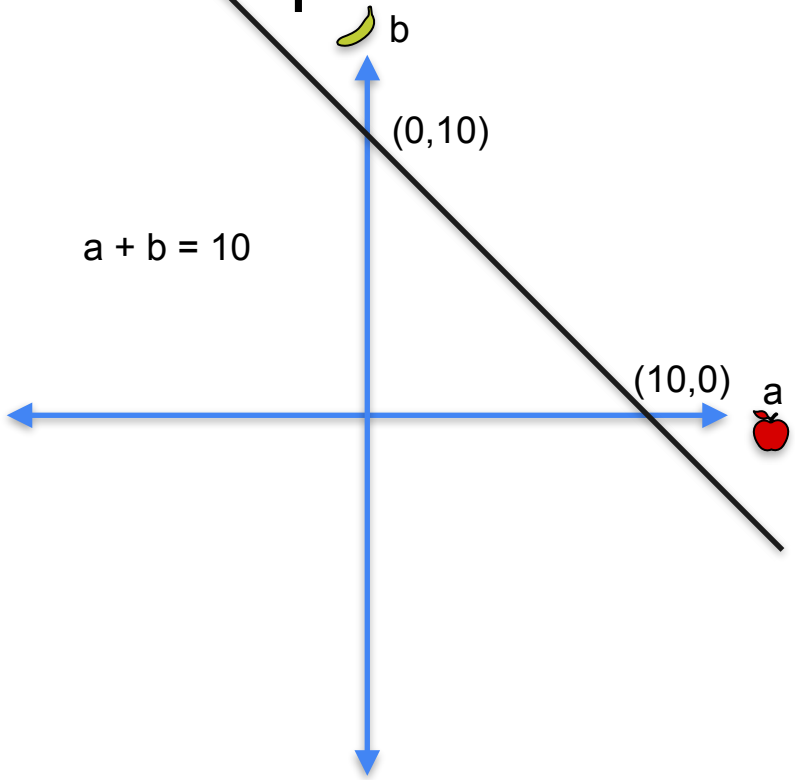

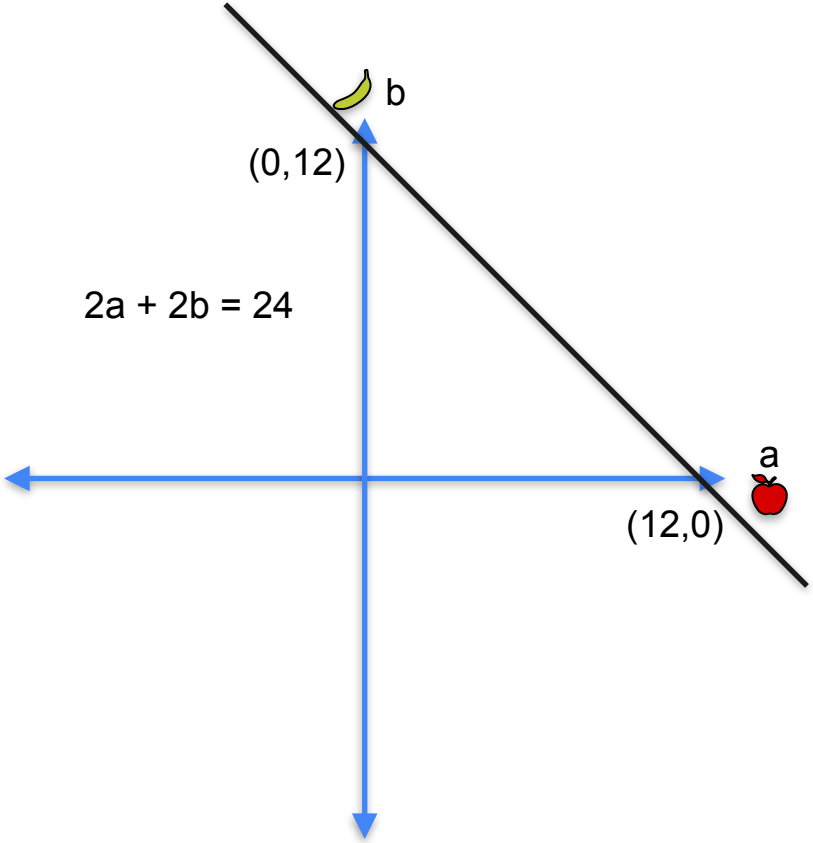

Linear equation → line

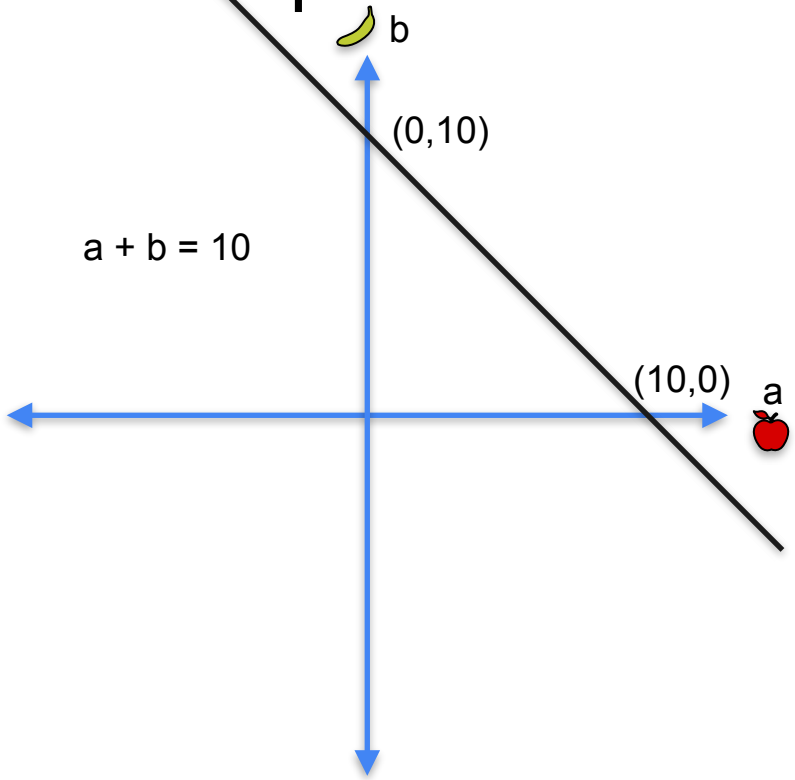

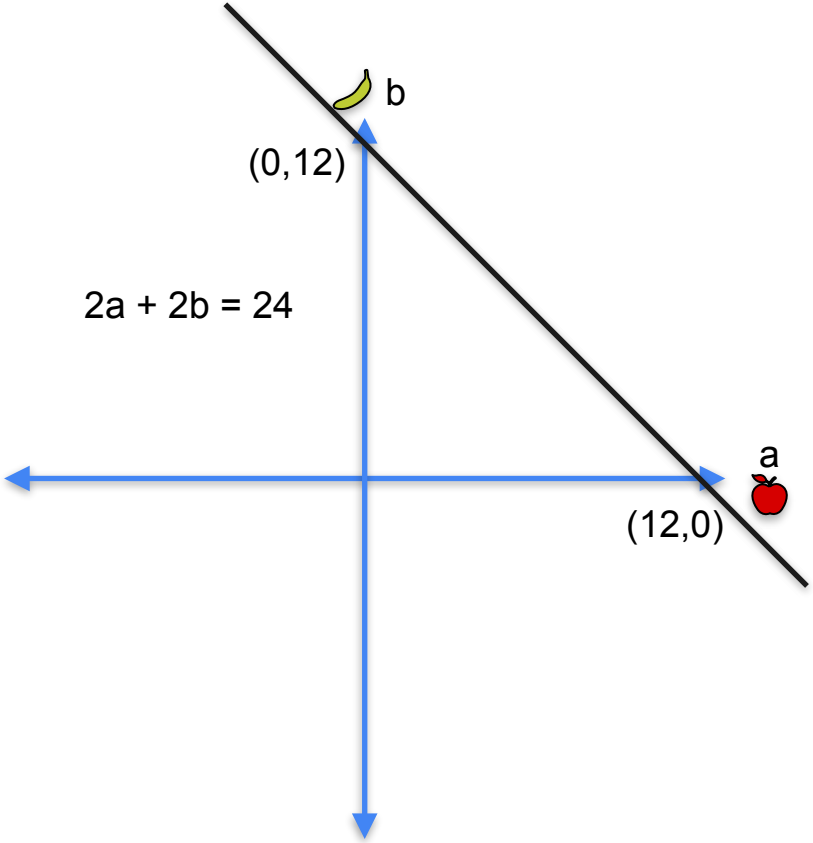

Linear equation → line

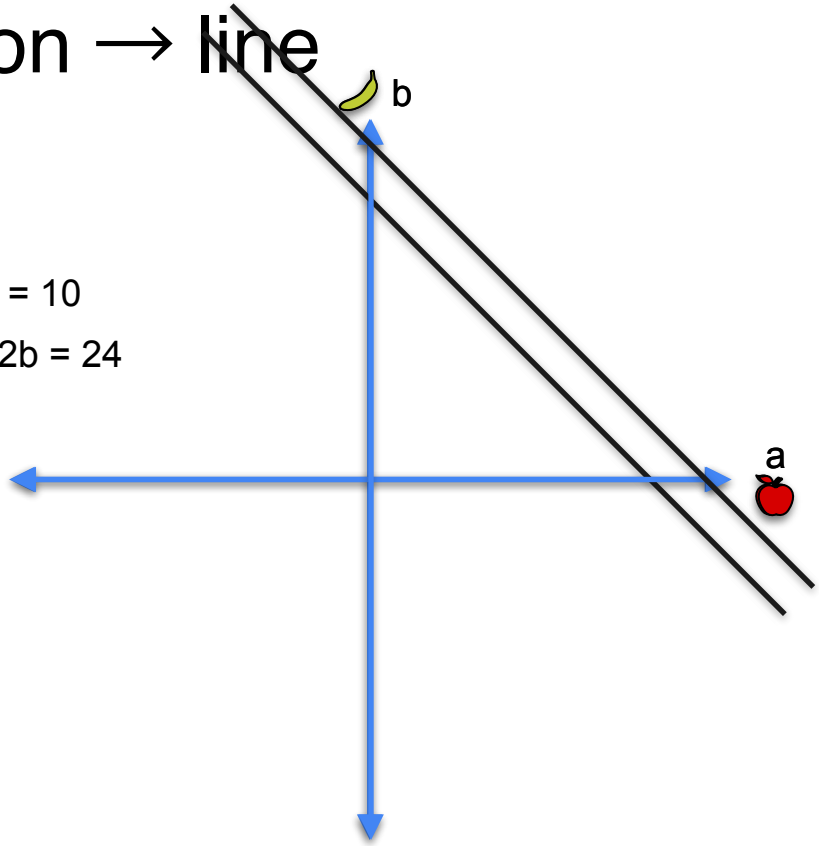

$a + b = 10$

$2a + 2b = 24$

Linear equation → line

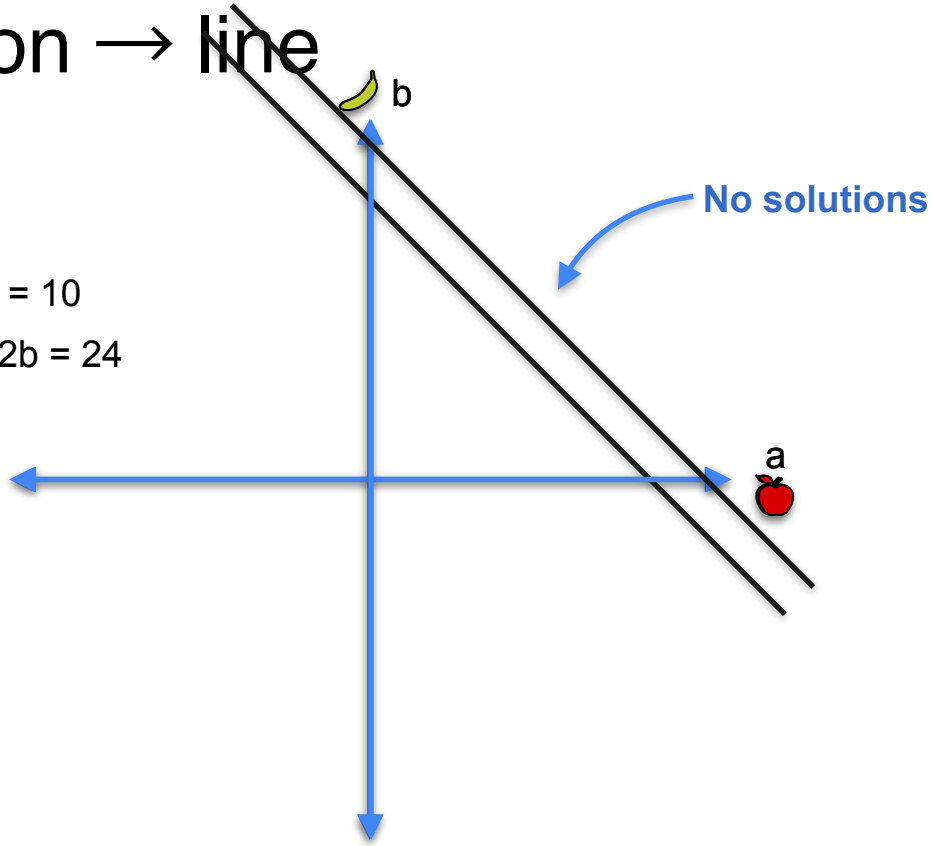

$a + b = 10$

$2a + 2b = 24$

Systems of equations as lines

Systems of equations as lines

System 1

- $a + b = 10$
- $a + 2b = 12$

Systems of equations as lines

System 1

- $a + b = 10$
- $a + 2b = 12$

System 2

- $a + b = 10$
- $2a + 2b = 20$

Systems of equations as lines

System 1

- $a + b = 10$
- $a + 2b = 12$

System 2

- $a + b = 10$
- $2a + 2b = 20$

System 3

- $a + b = 10$
- $2a + 2b = 24$

Systems of equations as lines

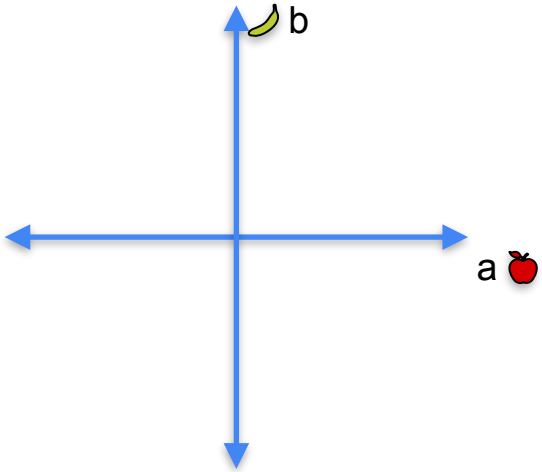

System 1

- $a + b = 10$
- $a + 2b = 12$

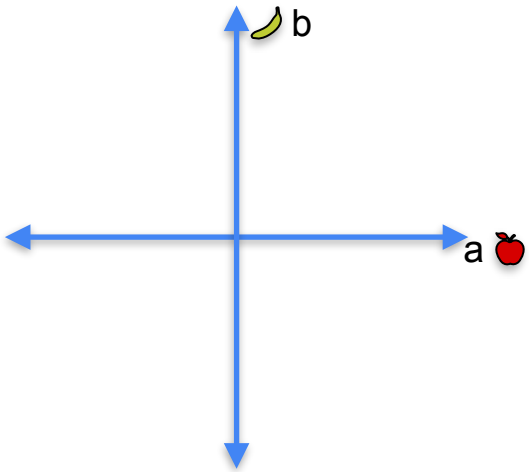

System 2

- $a + b = 10$
- $2a + 2b = 20$

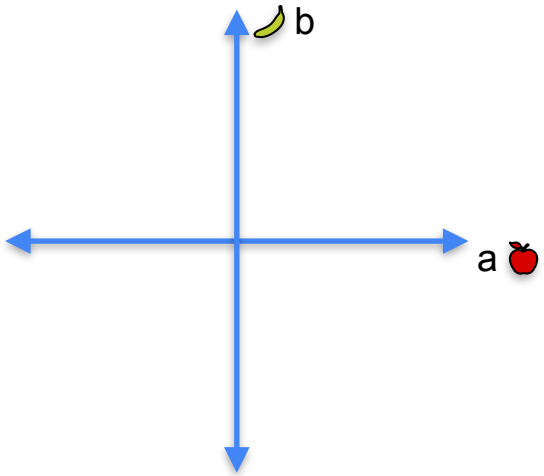

System 3

- $a + b = 10$
- $2a + 2b = 24$

Systems of equations as lines

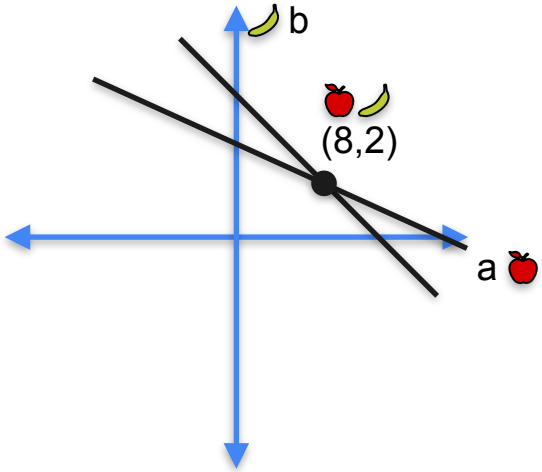

System 1

- a + b = 10
- a + 2b = 12

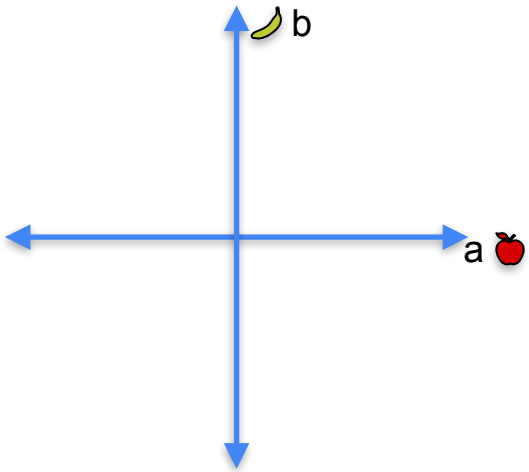

System 2

- a + b = 10
- 2a + 2b = 20

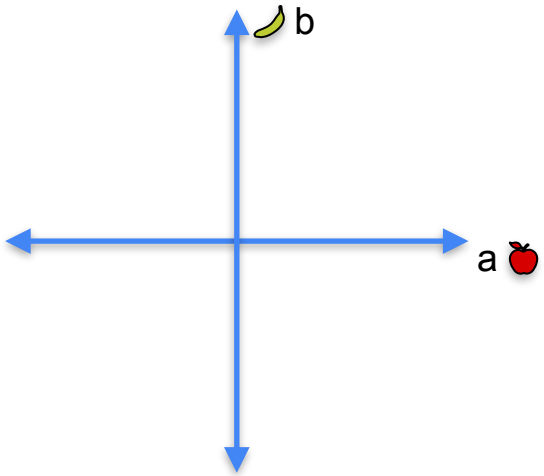

System 3

- a + b = 10
- 2a + 2b = 24

Systems of equations as lines

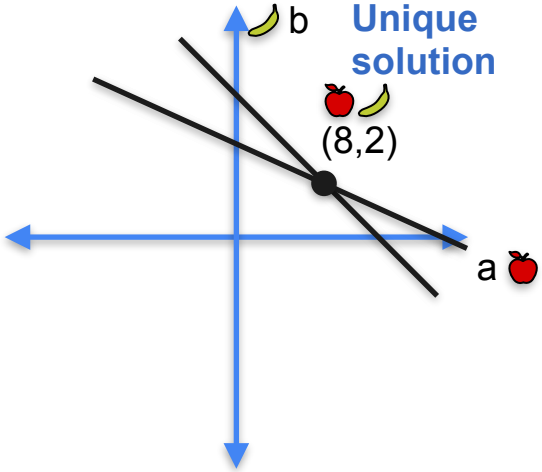

System 1

- a + b = 10
- a + 2b = 12

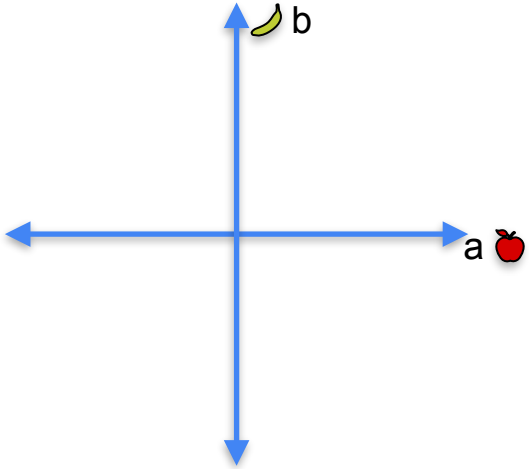

System 2

- a + b = 10
- 2a + 2b = 20

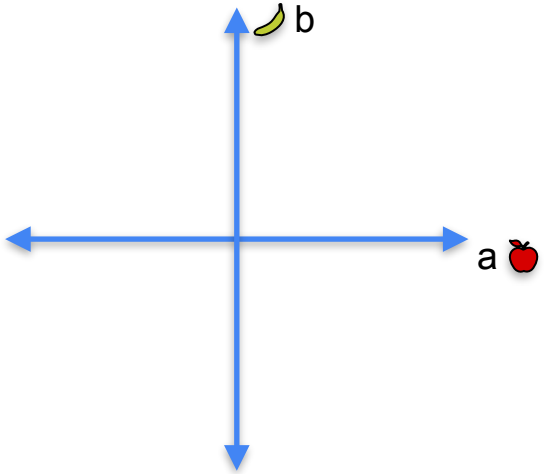

System 3

- a + b = 10
- 2a + 2b = 24

Systems of equations as lines

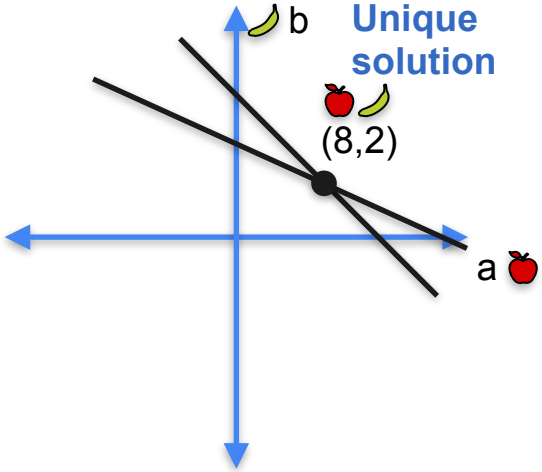

System 1

- a + b = 10
- a + 2b = 12

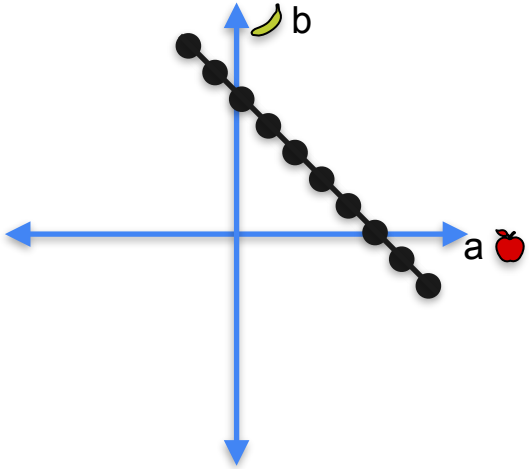

System 2

- a + b = 10
- 2a + 2b = 20

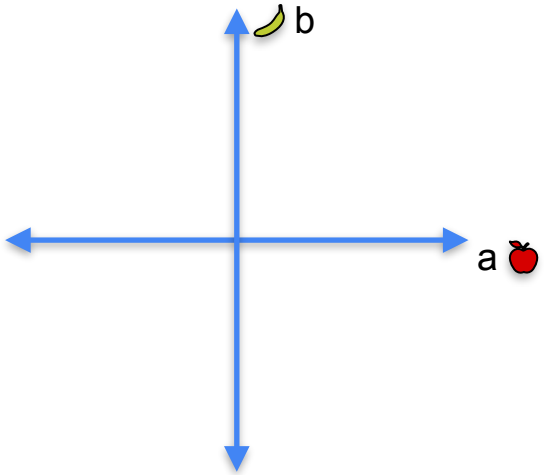

System 3

- a + b = 10
- 2a + 2b = 24

Systems of equations as lines

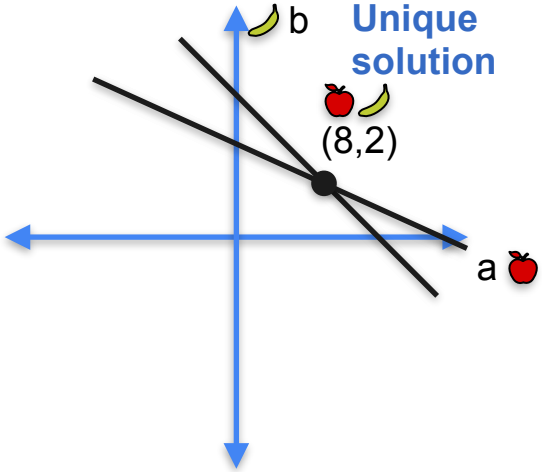

System 1

- a + b = 10
- a + 2b = 12

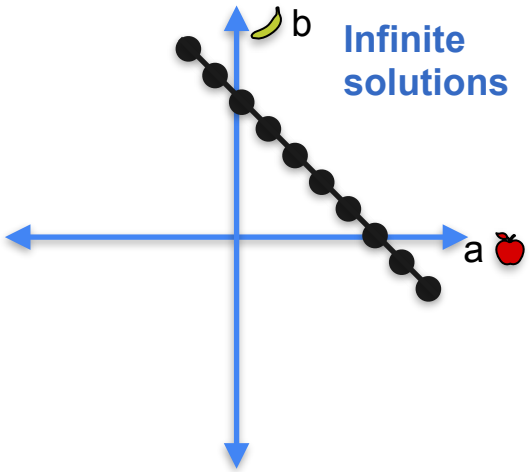

System 2

- a + b = 10
- 2a + 2b = 20

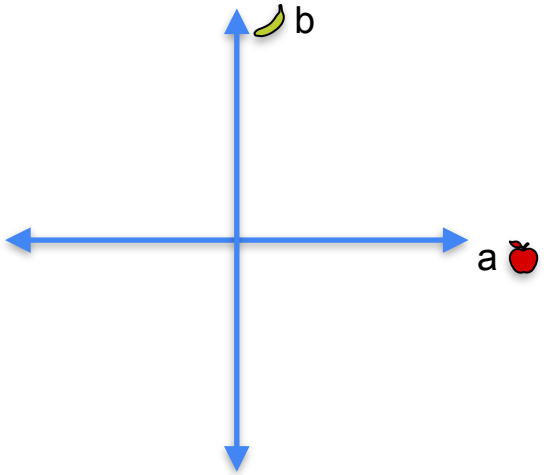

System 3

- a + b = 10
- 2a + 2b = 24

Systems of equations as lines

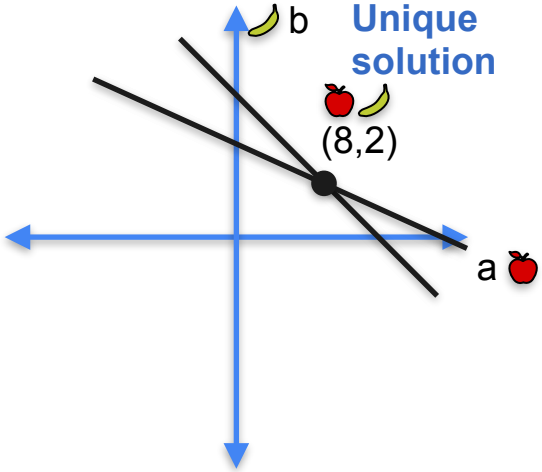

System 1

- a + b = 10
- a + 2b = 12

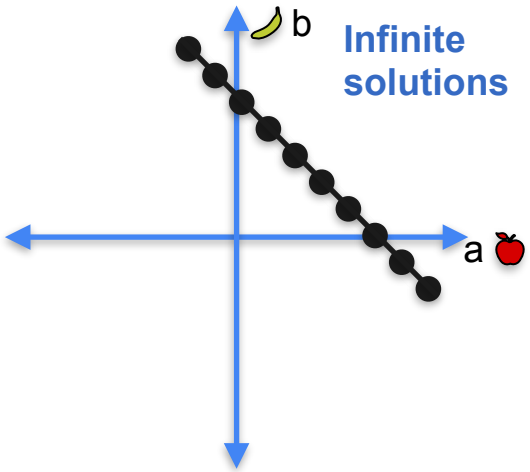

System 2

- a + b = 10
- 2a + 2b = 20

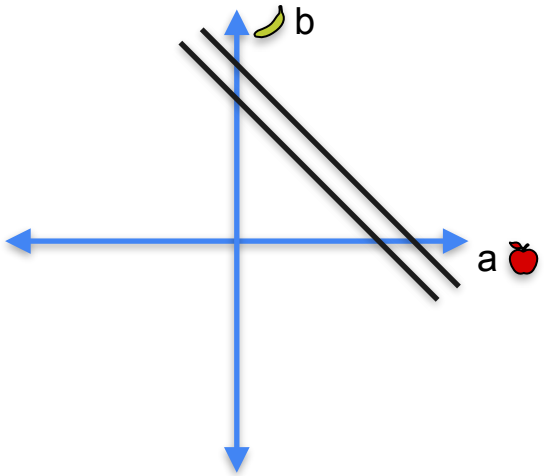

System 3

- a + b = 10
- 2a + 2b = 24

Systems of equations as lines

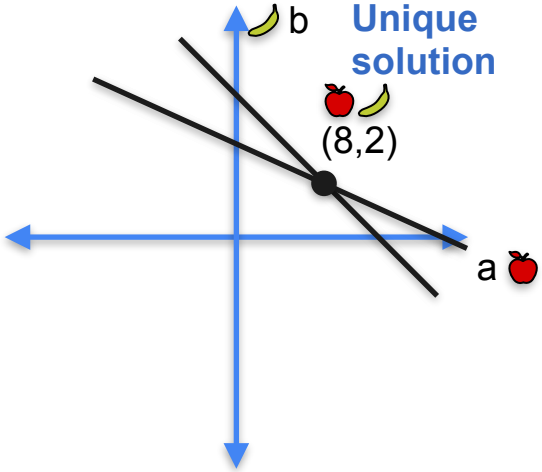

System 1

- a + b = 10
- a + 2b = 12

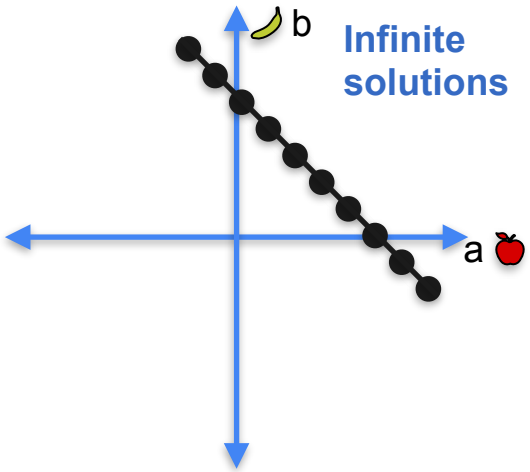

System 2

- a + b = 10
- 2a + 2b = 20

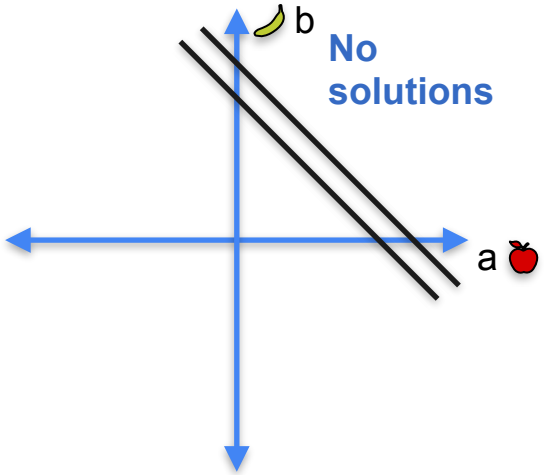

System 3

- a + b = 10
- 2a + 2b = 24

Systems of equations as lines

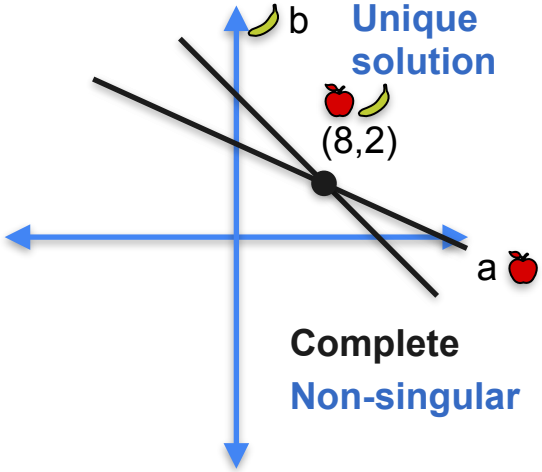

System 1

- a + b = 10
- a + 2b = 12

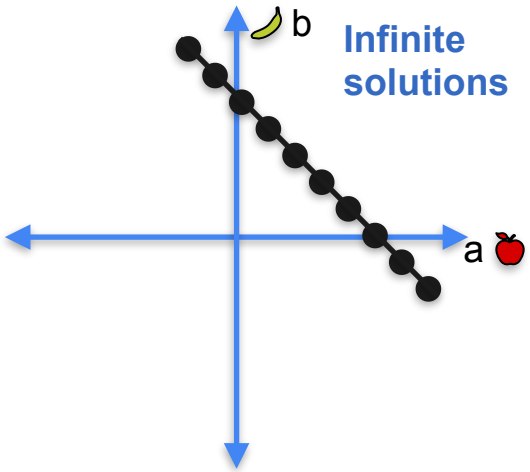

System 2

- a + b = 10
- 2a + 2b = 20

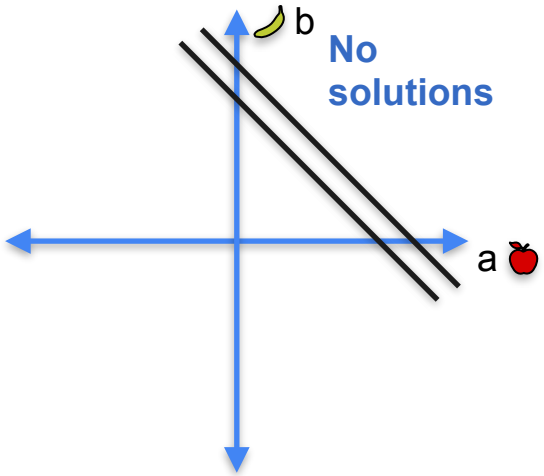

System 3

- a + b = 10
- 2a + 2b = 24

Systems of equations as lines

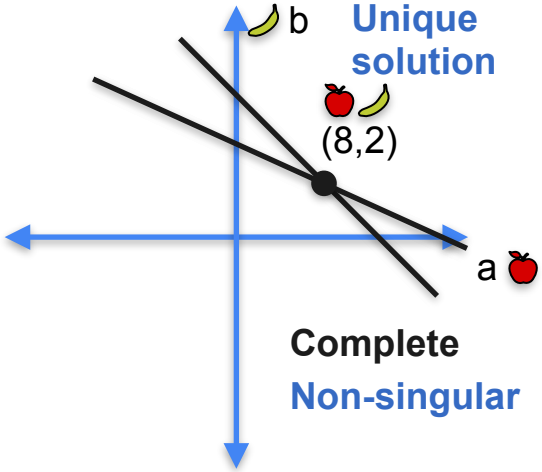

System 1

- a + b = 10
- a + 2b = 12

Complete

Non-singular

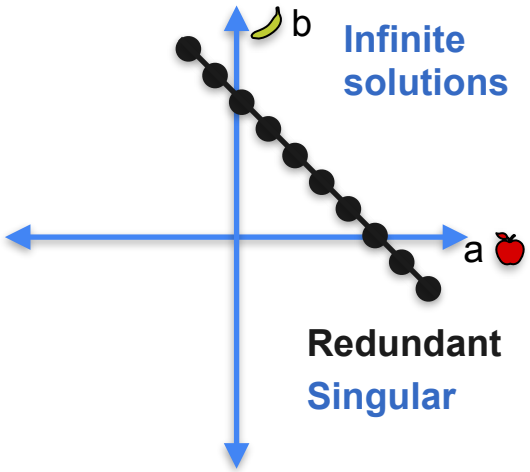

System 2

- a + b = 10
- 2a + 2b = 20

Redundant

Singular

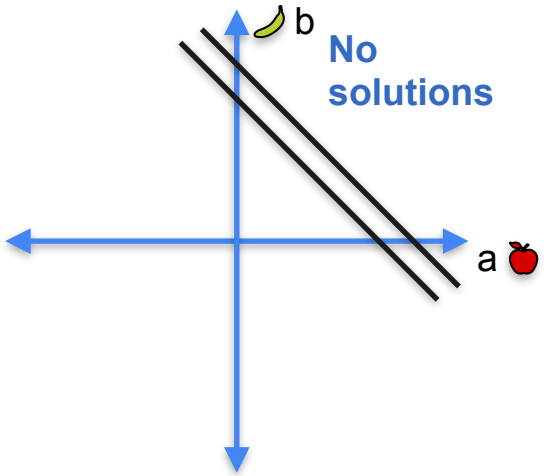

System 3

- a + b = 10
- 2a + 2b = 24

Systems of equations as lines

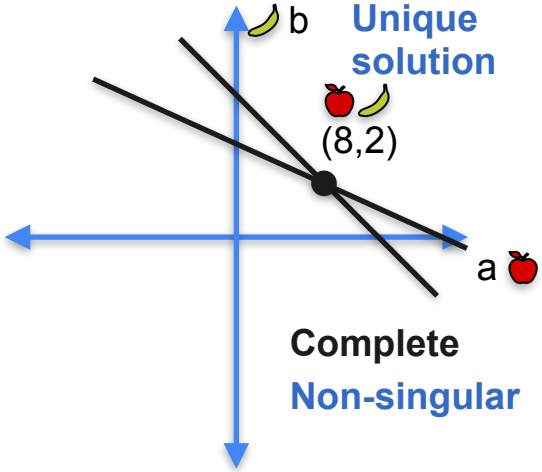

System 1

- a + b = 10
- a + 2b = 12

Complete

Non-singular

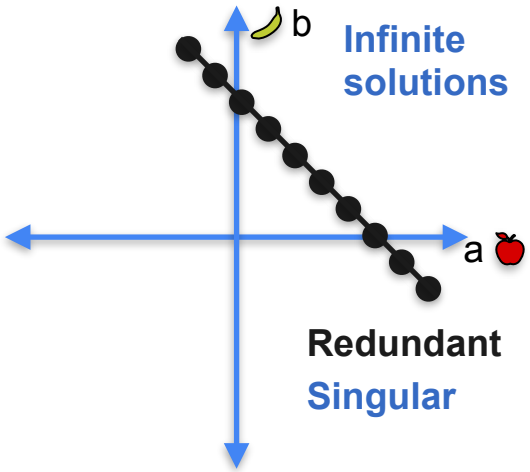

System 2

- a + b = 10
- 2a + 2b = 20

Redundant

Singular

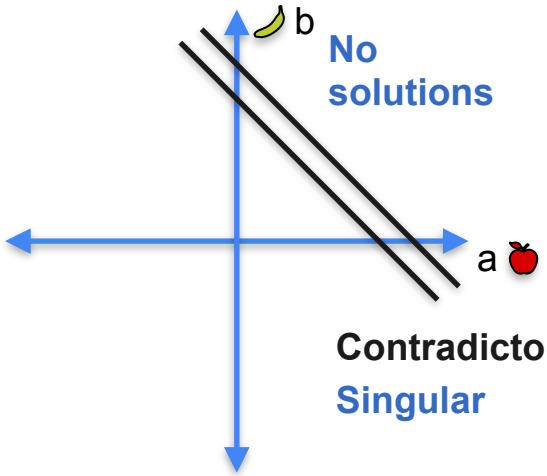

System 3

- a + b = 10
- 2a + 2b = 24

Contradictory

Singular

Quiz

Problem 1

Which of the following plots corresponds to the system of equations:

- $3a + 2b = 8$
- $2a - b = 3$

a)

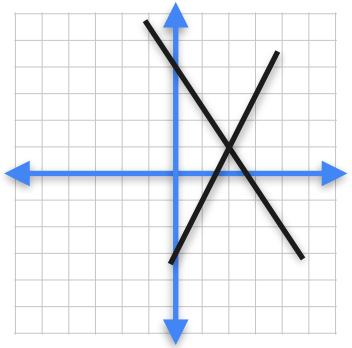

b)

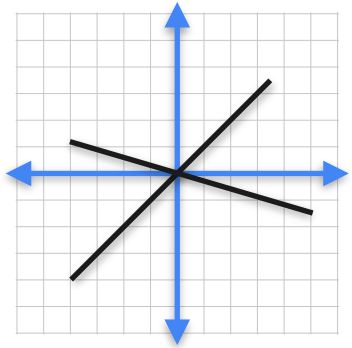

c)

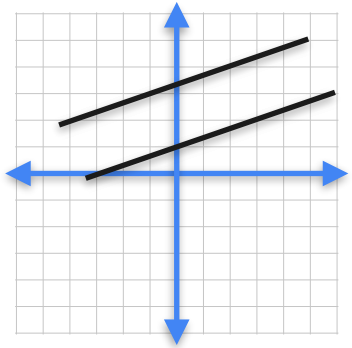

d)

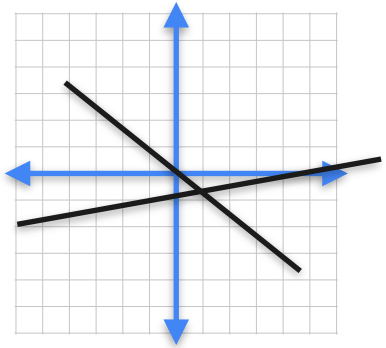

Problem 2

Is this system singular or non-singular?

Solution

Problem 1

a)

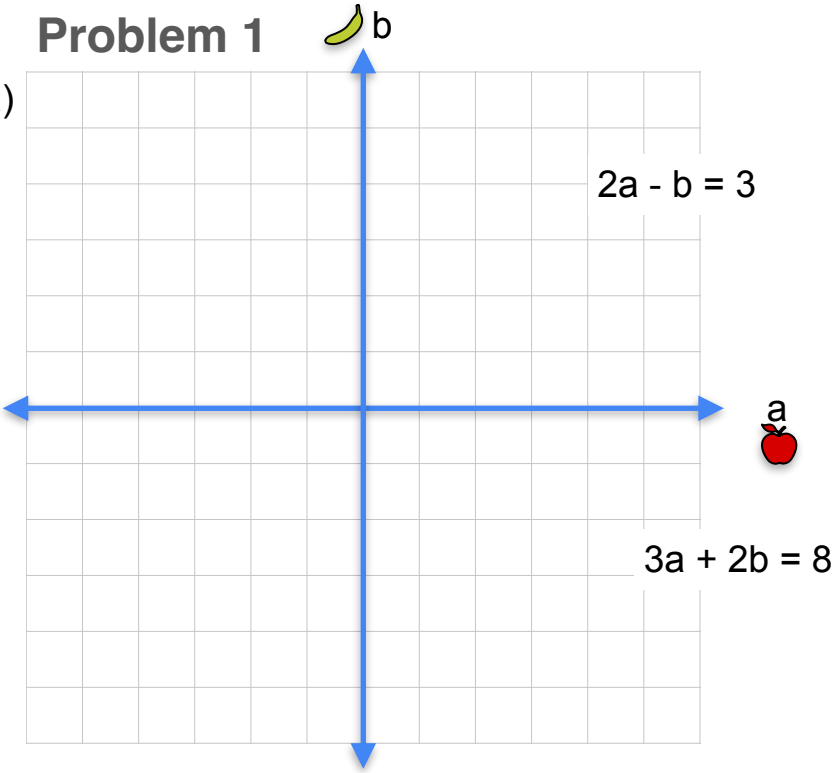

Problem 2

Since the lines cross at a unique point, the system is non-singular.

Solution

Problem 1

a)

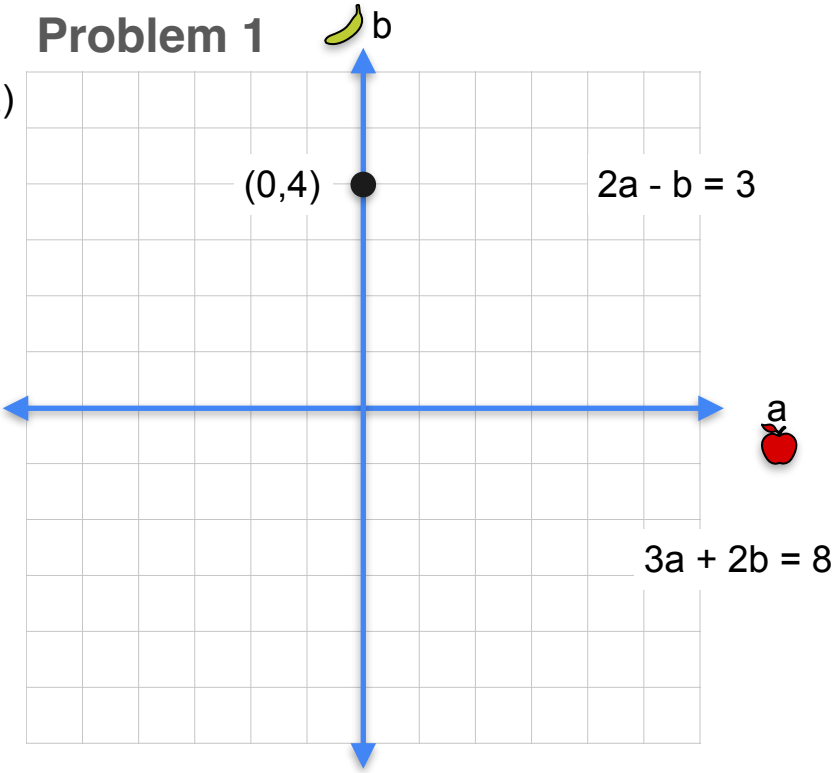

Problem 2

Since the lines cross at a unique point, the system is non-singular.

Solution

Problem 1

a)

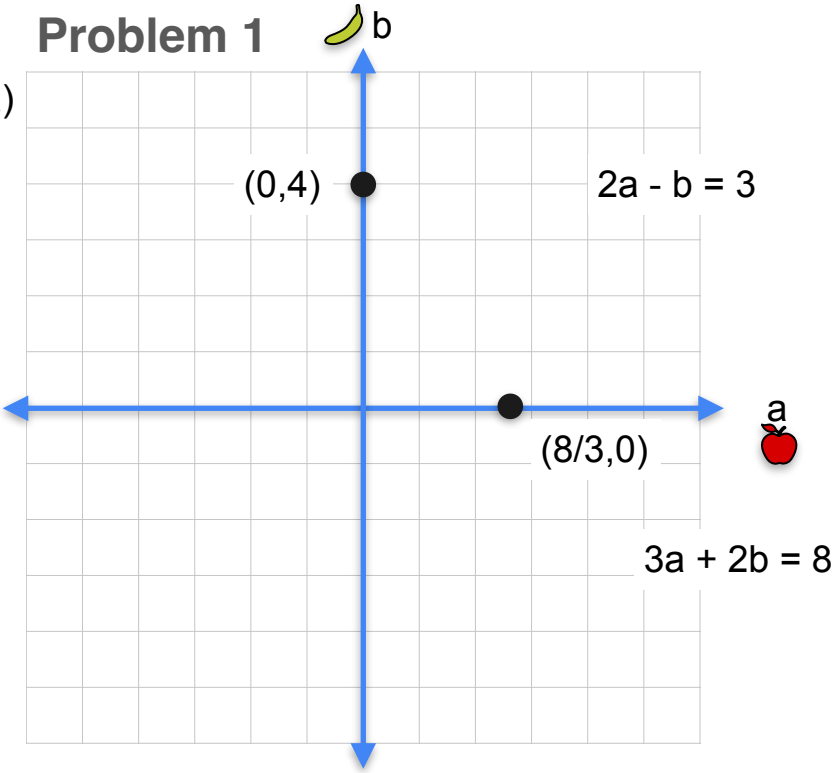

Problem 2

Since the lines cross at a unique point, the system is non-singular.

Solution

Problem 1

a)

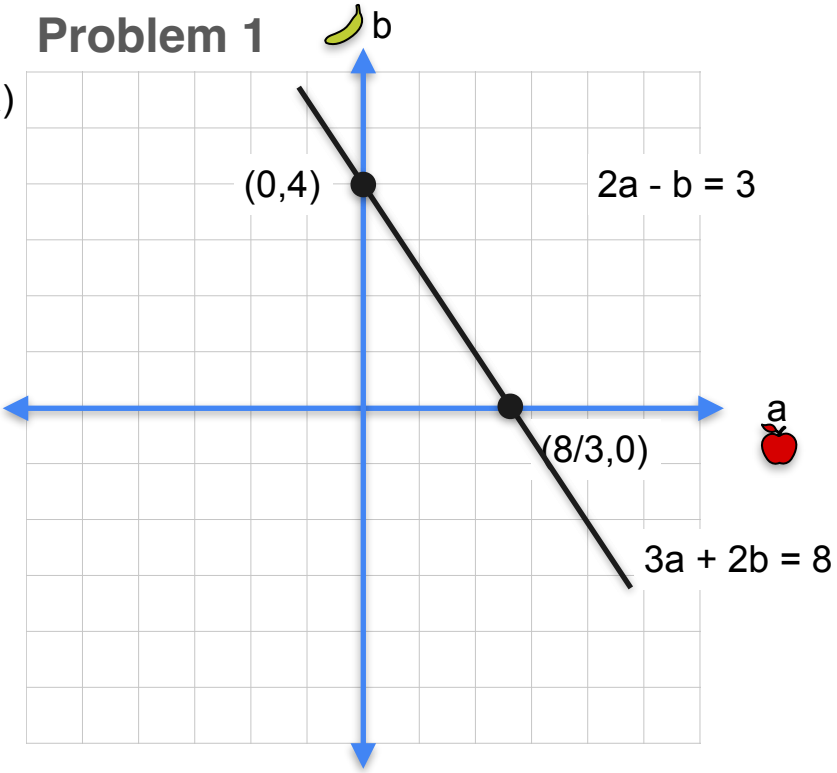

Problem 2

Since the lines cross at a unique point, the system is non-singular.

Solution

Problem 1

a)

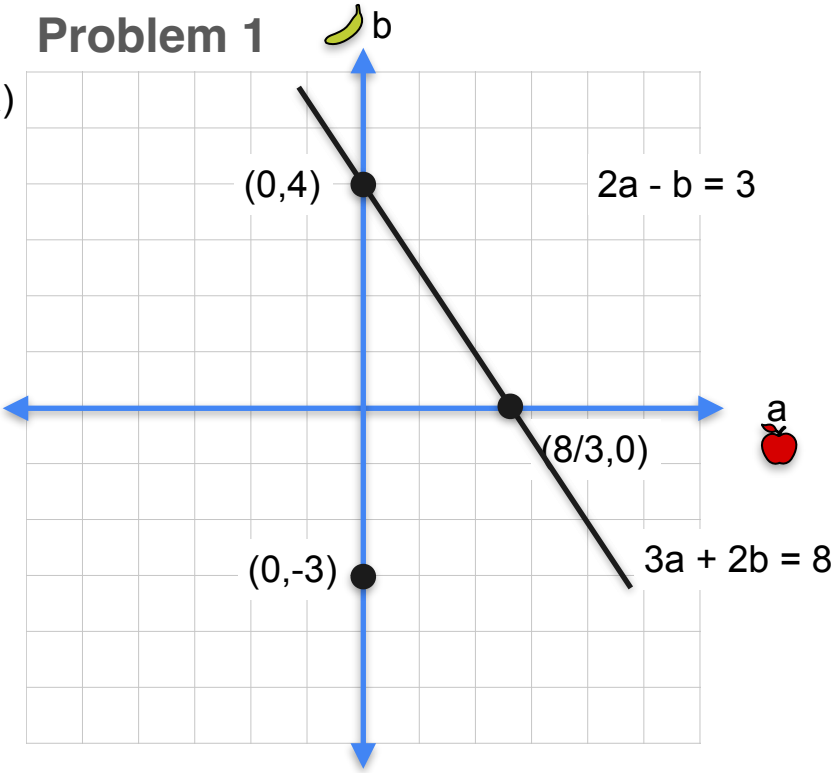

Problem 2

Since the lines cross at a unique point, the system is non-singular.

Solution

Problem 1

a)

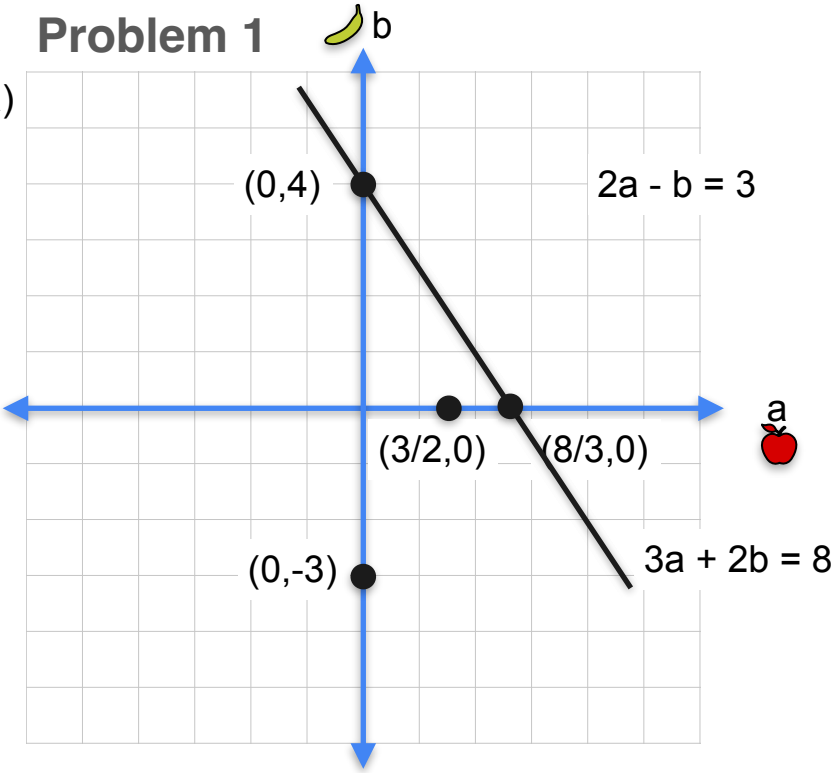

Problem 2

Since the lines cross at a unique point, the system is non-singular.

Solution

Problem 1

a)

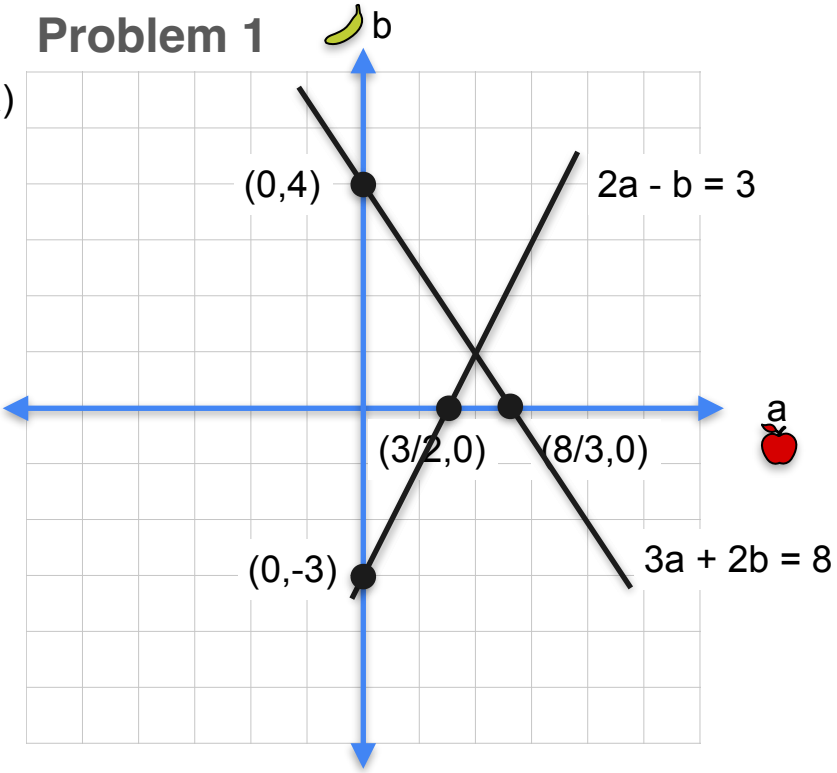

Problem 2

Since the lines cross at a unique point, the system is non-singular.

Solution

Problem 1

a)

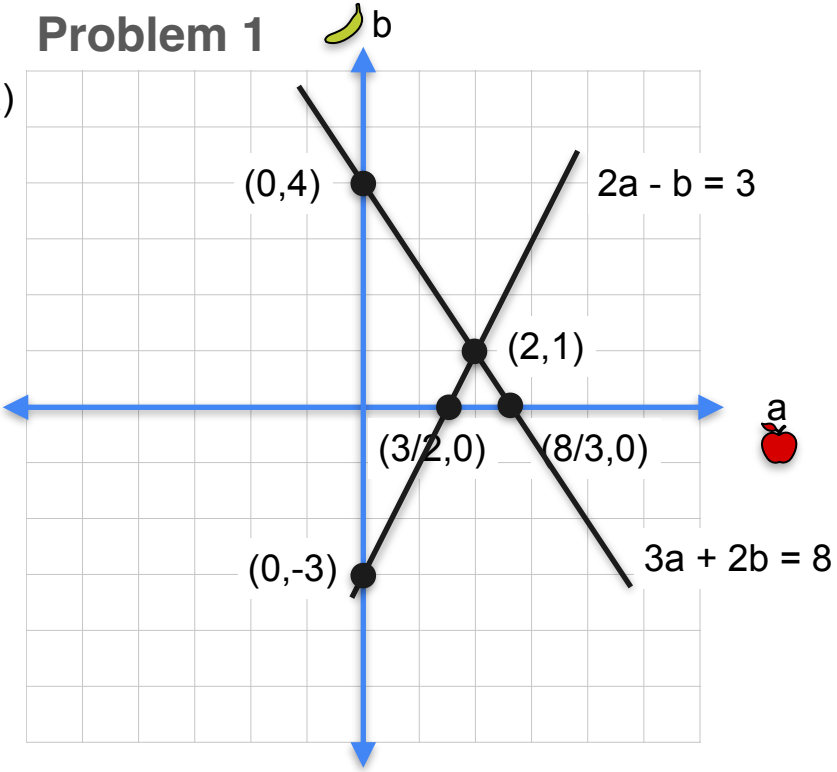

Problem 2

Since the lines cross at a unique point, the system is non-singular.

DeepLearning.AI

System of Linear Equations

A geometric notion of singularity

Systems of equations as lines

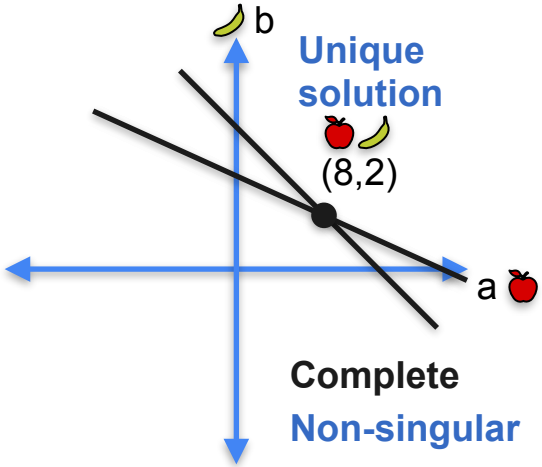

System 1

- a + b = 10
- a + 2b = 12

Complete

Non-singular

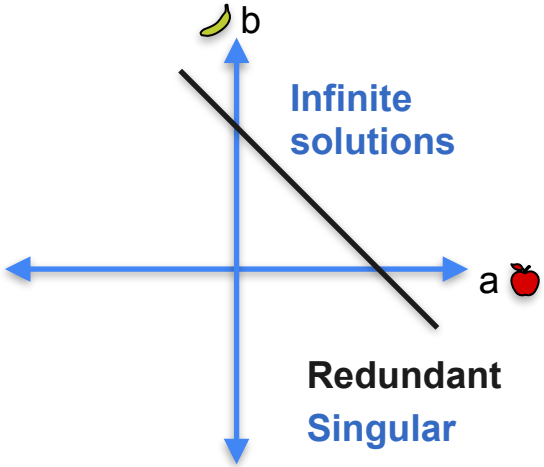

System 2

- a + b = 10
- 2a + 2b = 20

Redundant

Singular

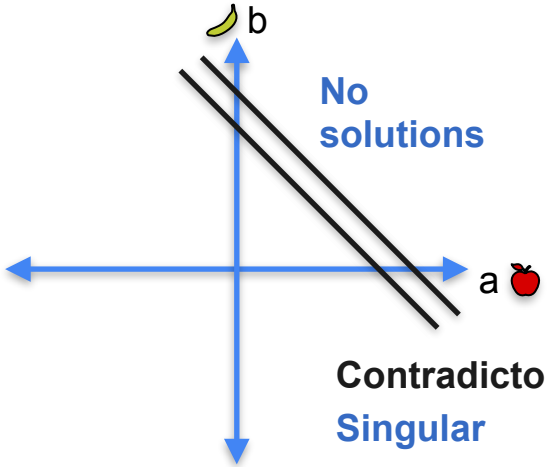

System 3

- a + b = 10
- 2a + 2b = 24

Contradictory

Singular

Systems of equations as lines

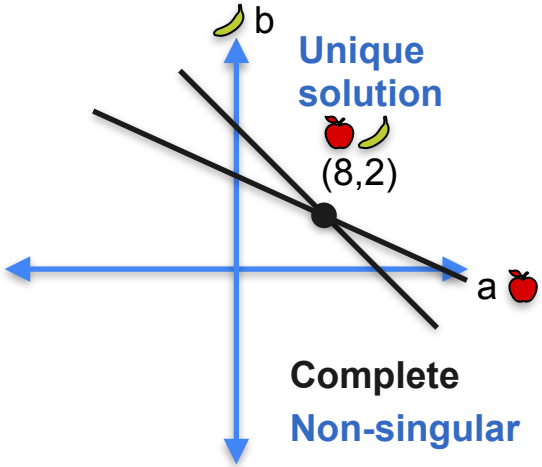

System 1

- a + b = 10
- a + 2b = 12

Complete

Non-singular

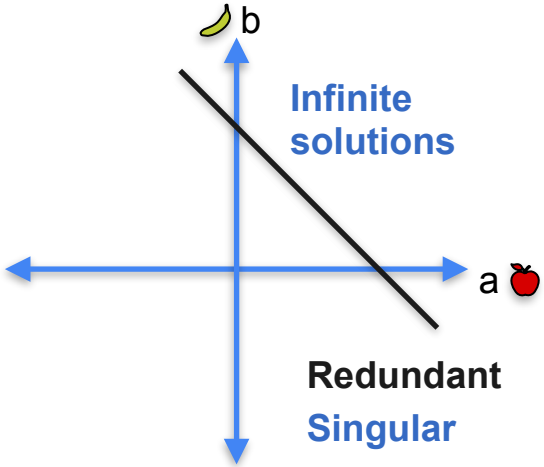

System 2

- a + b = 10
- 2a + 2b = 20

Redundant

Singular

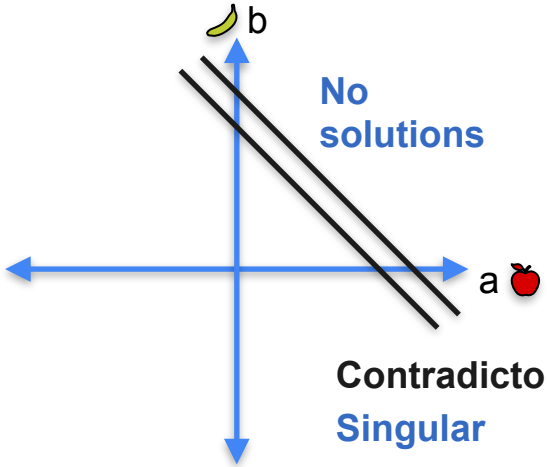

System 3

- a + b = 10
- 2a + 2b = 24

Contradictory

Singular

Systems of equations as lines

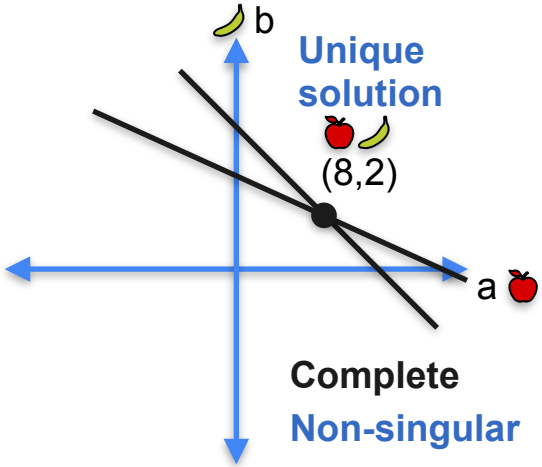

System 1

- a + b = 0
- a + 2b = 0

Complete

Non-singular

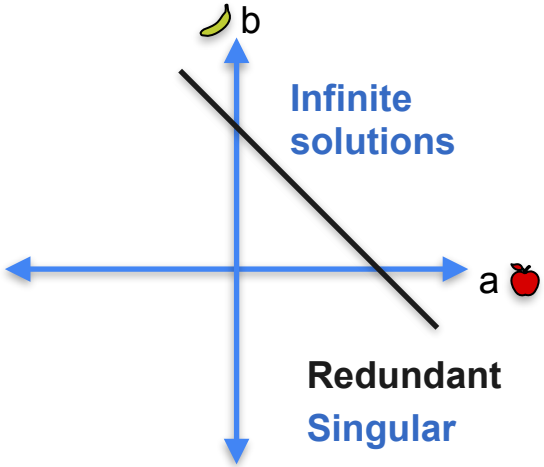

System 2

- a + b = 10
- 2a + 2b = 20

Redundant

Singular

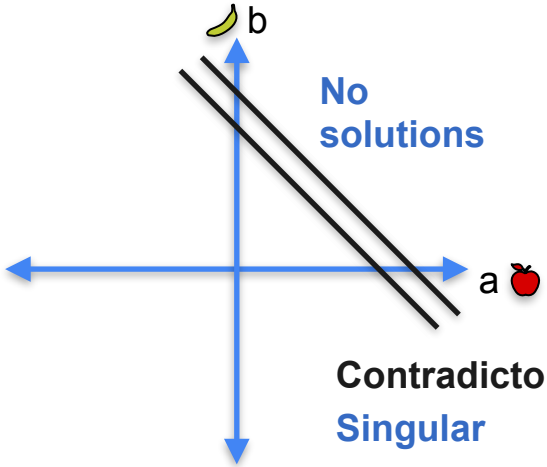

System 3

- a + b = 10
- 2a + 2b = 24

Contradictory

Singular

Systems of equations as lines

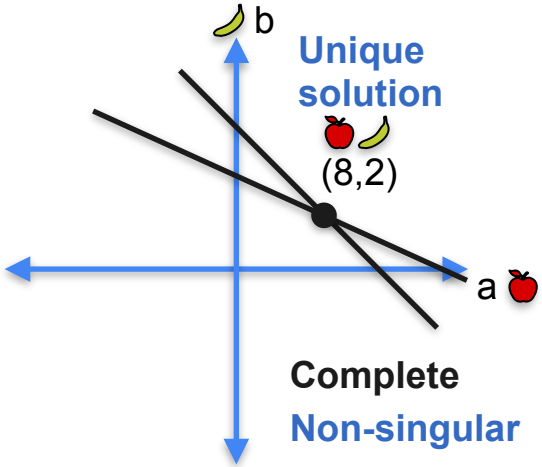

System 1

- a + b = 0
- a + 2b = 0

Complete

Non-singular

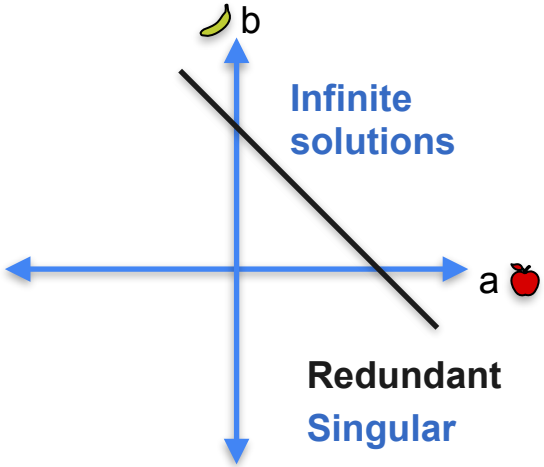

System 2

- a + b = 0
- 2a + 2b = 0

Redundant

Singular

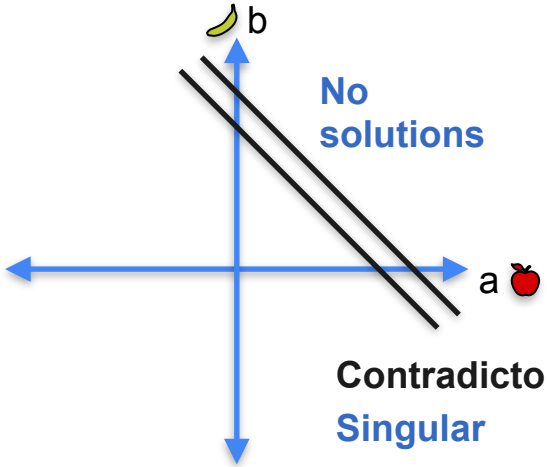

System 3

- a + b = 10
- 2a + 2b = 24

Contradictory

Singular

Systems of equations as lines

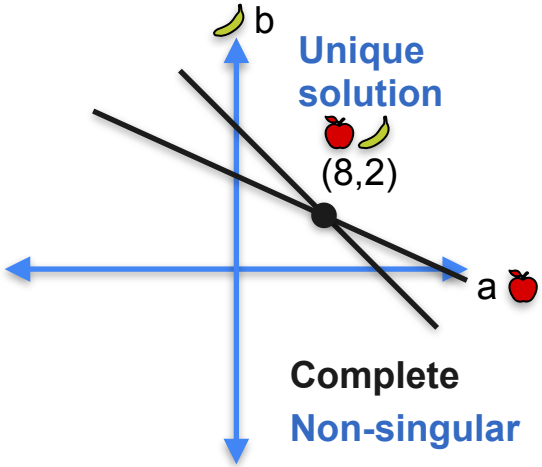

System 1

- a + b = 0
- a + 2b = 0

Complete

Non-singular

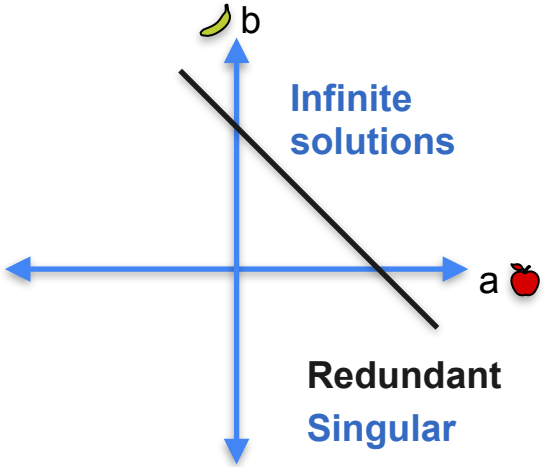

System 2

- a + b = 0
- 2a + 2b = 0

Redundant

Singular

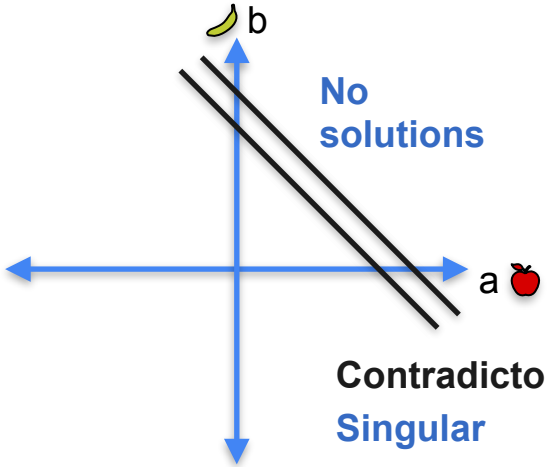

System 3

- a + b = 0
- 2a + 2b = 0

Contradictory

Singular

Systems of equations as lines

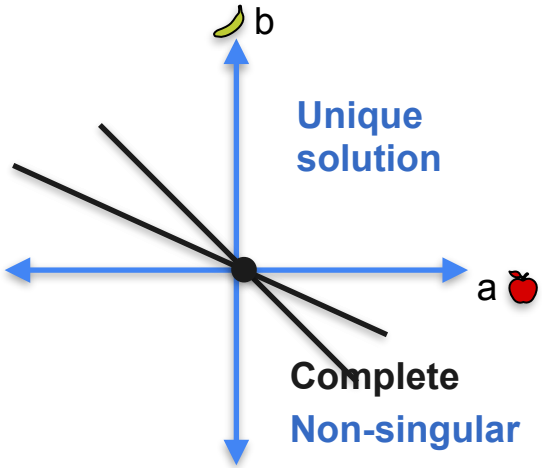

System 1

- a + b = 0
- a + 2b = 0

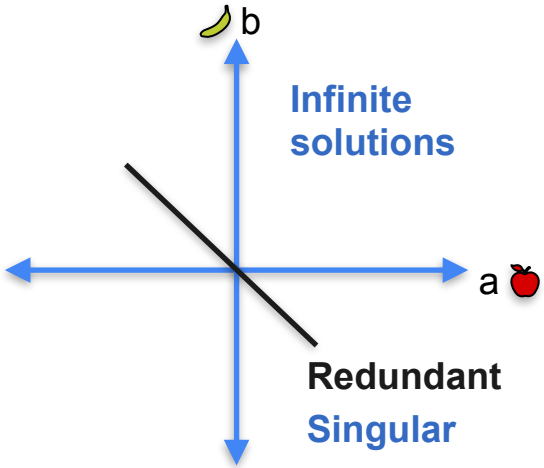

System 2

- a + b = 0
- 2a + 2b = 0

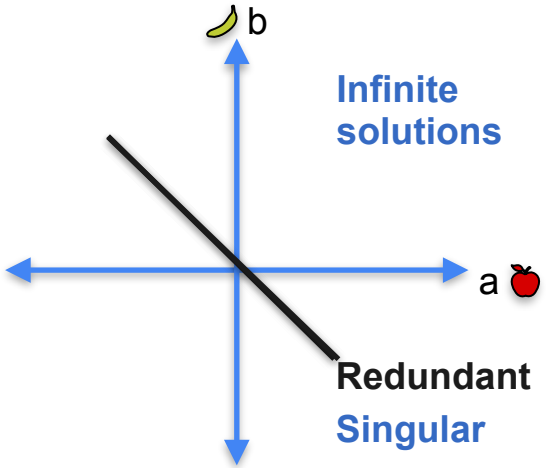

System 3

- a + b = 0
- 2a + 2b = 0

DeepLearning.AI

System of Linear Equations

Singular vs nonsingular matrices

Systems of equations as matrices

System 1

- $a + b = 0$
- $a + 2b = 0$

System 2

- $a + b = 0$
- $2a + 2b = 0$

Systems of equations as matrices

System 1

- $a + b = 0$
- $a + 2b = 0$

1	1
1	2

System 2

- $a + b = 0$
- $2a + 2b = 0$

Systems of equations as matrices

System 1

- $a + b = 0$
- $a + 2b = 0$

1	1
1	2

System 2

- $a + b = 0$
- $2a + 2b = 0$

1	1
2	2

Systems of equations as matrices

System 1

- a + b = 0
- a + 2b = 0

1	1
1	2

Non-singular system

(Unique solution)

System 2

- a + b = 0
- 2a + 2b = 0

1	1
2	2

Systems of equations as matrices

System 1

- a + b = 0
- a + 2b = 0

1	1
1	2

Non-singular system

Non-singular matrix

(Unique solution)

System 2

- a + b = 0
- 2a + 2b = 0

1	1
2	2

Systems of equations as matrices

System 1

- a + b = 0
- a + 2b = 0

1	1
1	2

Non-singular system

Non-singular matrix

(Unique solution)

System 2

- a + b = 0
- 2a + 2b = 0

1	1
2	2

Singular system

(Infinitely many solutions)

Systems of equations as matrices

System 1

- a + b = 0
- a + 2b = 0

1	1
1	2

Non-singular system

Non-singular matrix

(Unique solution)

System 2

- a + b = 0
- 2a + 2b = 0

1	1
2	2

Singular system

Singular matrix

(Infinitely many solutions)

DeepLearning.AI

System of Linear Equations

Linear dependence and independence

Linear dependence between rows

Non-singular

- a + b = 0
- a + 2b = 0

1	1
1	2

Singular system

- a + b = 0
- 2a + 2b = 0

1	1
2	2

Linear dependence between rows

Non-singular

- a + b = 0
- a + 2b = 0

1	1
1	2

Singular system

- a + b = 0
- 2a + 2b = 0

1	1
2	2

Second equation is a multiple of the first one

Linear dependence between rows

Non-singular

- $a + b = 0$
- $a + 2b = 0$

1	1
1	2

Singular system

- $a + b = 0$
- $2a + 2b = 0$

1	1
2	2

Second equation is a multiple of the first one

Second row is a multiple of the first row

Linear dependence between rows

Non-singular

- $a + b = 0$
- $a + 2b = 0$

1	1
1	2

Singular system

- $a + b = 0$
- $2a + 2b = 0$

1	1
2	2

Second equation is a multiple of the first one

Second row is a multiple of the first row

Rows are *linearly dependent*

Linear dependence between rows

Non-singular

- a + b = 0
- a + 2b = 0

1	1
1	2

No equation is a multiple of the other one

Singular system

- a + b = 0
- 2a + 2b = 0

1	1
2	2

Second equation is a multiple of the first one

Second row is a multiple of the first row

Rows are *linearly dependent*

Linear dependence between rows

Non-singular

- a + b = 0
- a + 2b = 0

1	1
1	2

No equation is a multiple of the other one

No row is a multiple of the other one

Singular system

- a + b = 0
- 2a + 2b = 0

1	1
2	2

Second equation is a multiple of the first one

Second row is a multiple of the first row

Rows are *linearly dependent*

Linear dependence between rows

Non-singular

- a + b = 0
- a + 2b = 0

1	1
1	2

No equation is a multiple of the other one

No row is a multiple of the other one

Rows are *linearly independent*

Singular system

- a + b = 0
- 2a + 2b = 0

1	1
2	2

Second equation is a multiple of the first one

Second row is a multiple of the first row

Rows are *linearly dependent*

DeepLearning.AI

System of Linear Equations

The determinant

Linear dependence between rows

Non-singular matrix

1	1
1	2

Singular matrix

1	1
2	2

Linear dependence between rows

Non-singular matrix

1	1
1	2

Singular matrix

1	1
2	2

Linear dependence between rows

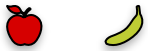

Non-singular matrix

1	1
1	2

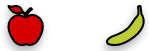

Singular matrix

1	1
2	2

1	1

Linear dependence between rows

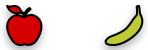

Non-singular matrix

1	1
1	2

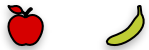

Singular matrix

1	1
2	2

1	1	x 2	=

Linear dependence between rows

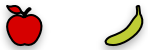

Non-singular matrix

1	1
1	2

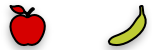

Singular matrix

1	1
2	2

1	1	x 2	=	2	2

Linear dependence between rows

Non-singular matrix

1	1
1	2

Singular matrix

1	1
2	2

1	1	x 2	=	2	2

Rows linearly dependent

Linear dependence between rows

Non-singular matrix

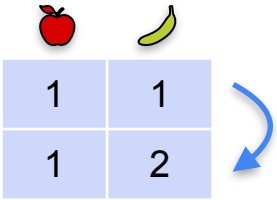

Singular matrix

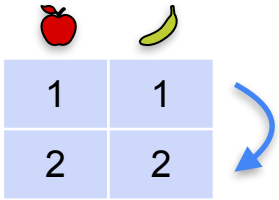

1	1	x 2	=	2	2

Rows linearly dependent

Linear dependence between rows

Non-singular matrix

1	1
1	2

1	1

Singular matrix

1	1
2	2

1	1	x 2	=	2	2

Rows linearly dependent

Linear dependence between rows

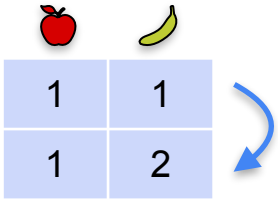

Non-singular matrix

1	1
1	2

1	1	x ?	=

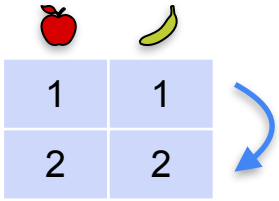

Singular matrix

1	1
2	2

1	1	x 2	=	2	2

Rows linearly dependent

Linear dependence between rows

Non-singular matrix

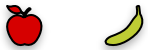

1	1
1	2

1	1	x ?	=	1	2

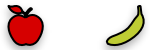

Singular matrix

1	1
2	2

1	1	x 2	=	2	2

Rows linearly dependent

Linear dependence between rows

Non-singular matrix

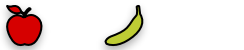

1	1
1	2

1	1	x ?	=	1	2

Rows linearly independent

Singular matrix

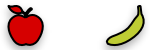

1	1
2	2

1	1	x 2	=	2	2

Rows linearly dependent

Determinant

a	b
c	d

Matrix is singular if

a	b	* k	=	c	d

Determinant

$$ak = c$$

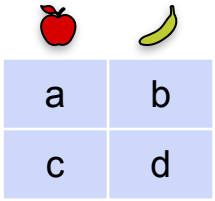

Matrix is singular if

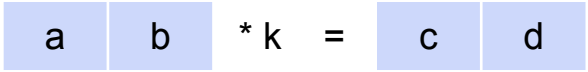

Determinant

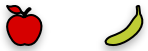

a	b
c	d

$$ak = c$$

$$bk = d$$

Matrix is singular if

a	b	* k	=	c	d

Determinant

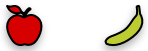

a	b
c	d

$$ak = c$$

$$bk = d$$

$$\frac{c}{a} = \frac{d}{b} = k$$

Matrix is singular if

a	b	* k	=	c	d

Determinant

a	b
c	d

Matrix is singular if

a	b	* k	=	c	d

$$ak = c$$

$$bk = d$$

$$\frac{c}{a} = \frac{d}{b} = k$$

$$ad = bc$$

Determinant

a	b
c	d

Matrix is singular if

a	b	* k	=	c	d

$$ak = c$$

$$bk = d$$

$$\frac{c}{a} = \frac{d}{b} = k$$

$$ad = bc$$

$$ad - bc = 0$$

Determinant

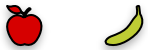

a	b
c	d

Matrix is singular if

a	b	* k	=	c	d

$$ak = c$$

$$bk = d$$

$$\frac{c}{a} = \frac{d}{b} = k$$

$$ad = bc$$

Determinant

$$\boxed{ad - bc} = 0$$

Determinant

a	b
c	d

Determinant $= ad - bc$

$$ak = c$$

$$bk = d$$

$$\frac{c}{a} = \frac{d}{b} = k$$

$$ad = bc$$

Matrix is singular if

a	b	* k	=	c	d

Determinant

$$\boxed{ad - bc} = 0$$

Determinant

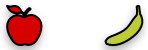

a	b
c	d

Determinant $= ad - bc$

a	
	d

$$ak = c$$

$$bk = d$$

$$\frac{c}{a} = \frac{d}{b} = k$$

$$ad = bc$$

Matrix is singular if

a	b	* k	=	c	d

Determinant

$$\boxed{ad - bc} = 0$$

Determinant

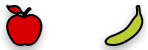

a	b
c	d

Determinant $= ad - bc$

a		-
	d	

$$ak = c$$

$$bk = d$$

$$\frac{c}{a} = \frac{d}{b} = k$$

$$ad = bc$$

Matrix is singular if

a	b	* k	=	c	d

Determinant

$$\boxed{ad - bc} = 0$$

Determinant

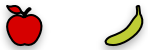

a	b
c	d

Determinant $= ad - bc$

a d - b c

$$ak = c$$

$$bk = d$$

$$\frac{c}{a} = \frac{d}{b} = k$$

Matrix is singular if

a	b	* k =	c	d	

$$ad = bc$$

Determinant

$$\boxed{ad - bc} = 0$$

Determinant

Non-singular matrix

1	1
1	2

Singular matrix

1	1
2	2

Determinant

Non-singular matrix

1	1
1	2

Determinant

$$\begin{matrix} 1 & \\ & 2 \end{matrix} - \begin{matrix} & 1 \\ 1 & \end{matrix}$$

Singular matrix

1	1
2	2

Determinant

Non-singular matrix

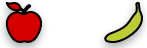

1	1
1	2

Determinant

$$\begin{matrix} 1 & & \\ & 2 & \end{matrix} \; - \; \begin{matrix} & & 1 \\ & 1 & \end{matrix}$$

$$1 \cdot 2 - 1 \cdot 1 = 1$$

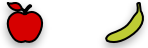

Singular matrix

1	1
2	2

Determinant

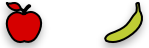

Non-singular matrix

1	1
1	2

Determinant

$$\begin{matrix} 1 & & \\ & 2 & \end{matrix} - \begin{matrix} & & 1 \\ & 1 & \end{matrix}$$

$$1 \cdot 2 - 1 \cdot 1 = 1$$

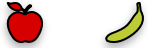

Singular matrix

1	1
2	2

Determinant

$$\begin{matrix} 1 & & \\ & 2 & \end{matrix} - \begin{matrix} & & 1 \\ & 2 & \end{matrix}$$

Determinant

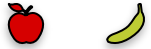

Non-singular matrix

1	1
1	2

Determinant

$$\begin{matrix} 1 & & \\ & 2 & \end{matrix} - \begin{matrix} & & 1 \\ & 1 & \end{matrix}$$

$$1 \cdot 2 - 1 \cdot 1 = 1$$

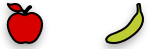

Singular matrix

1	1
2	2

Determinant

$$\begin{matrix} 1 & & \\ & 2 & \end{matrix} - \begin{matrix} & & 1 \\ & 2 & \end{matrix}$$

$$1 \cdot 2 - 2 \cdot 1 = 0$$

Determinant

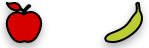

Non-singular matrix

1	1
1	2

Determinant

$$\begin{matrix} 1 & & \\ & 2 & \end{matrix} - \begin{matrix} & & 1 \\ & 1 & \end{matrix}$$

$$1 \cdot 2 - 1 \cdot 1 = 1$$

Singular matrix

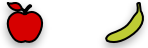

1	1
2	2

Determinant

$$\begin{matrix} 1 & & \\ & 2 & \end{matrix} - \begin{matrix} & & 1 \\ & 2 & \end{matrix}$$

$$1 \cdot 2 - 2 \cdot 1 = 0$$

Determinant

Non-singular matrix

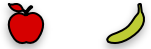

1	1
1	2

Determinant

$$\begin{matrix} 1 & & \\ & 2 & \end{matrix} \; - \; \begin{matrix} & & 1 \\ & 1 & \end{matrix}$$

$$1 \cdot 2 - 1 \cdot 1 = 1$$

Singular matrix

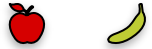

1	1
2	2

Determinant

$$\begin{matrix} 1 & & \\ & 2 & \end{matrix} \; - \; \begin{matrix} & & 1 \\ & 2 & \end{matrix}$$

$$1 \cdot 2 - 2 \cdot 1 = 0$$

Determinant and singularity

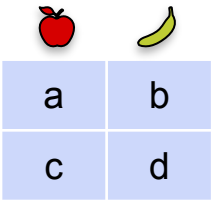

$$ad - bc$$

Determinant and singularity

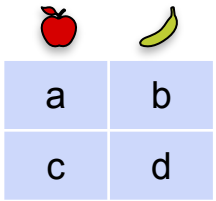

$$ad - bc$$

Matrix is singular ⟷ **Determinant is zero**

Quiz: Determinant

Problem 1: Find the determinant of the following matrices

Matrix 1

5	1
-1	3

Matrix 2

2	-1
-6	3

Problem 2: Are these matrices singular or non-singular?

Solutions: Determinant

Matrix 1: det = $5 \cdot 3 - 1 \cdot (-1) = 15 + 1 = 16$

5	1
-1	3

Non-singular

Matrix 2: det = $2 \cdot 3 - (-1) \cdot (-6) = 6 - 6 = 0$

2	-1
-6	3

Singular

DeepLearning.AI

System of Linear Equations

System of equations (3x3)

Quiz: Systems of equations

Problem 1: You're trying to figure out the price of apples, bananas, and cherries at the store. You go three days in a row, and bring this information.

- **Day 1:** You bought an apple, a banana, and a cherry, and paid $10.
- **Day 2:** You bought an apple, two bananas, and a cherry, and paid $15.
- **Day 3:** You bought an apple, a banana, and two cherries, and paid $12.

How much does each fruit cost?

Solution: Systems of equations

Solution: Systems of equations

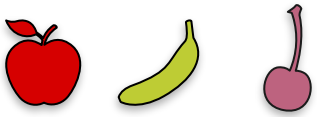

Solution: Systems of equations

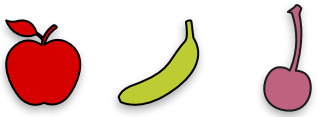

$10

Solution: Systems of equations

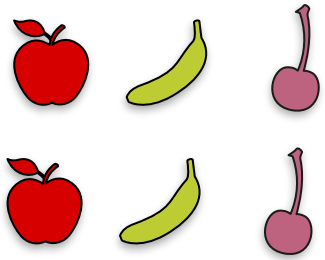

$10

Solution: Systems of equations

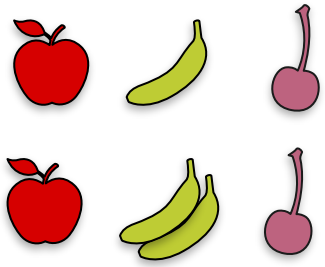

$10

Solution: Systems of equations

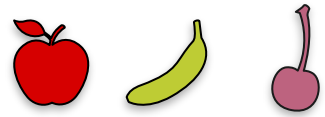

$10

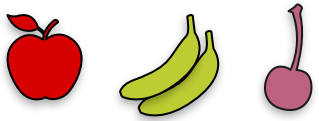

$15

Solution: Systems of equations

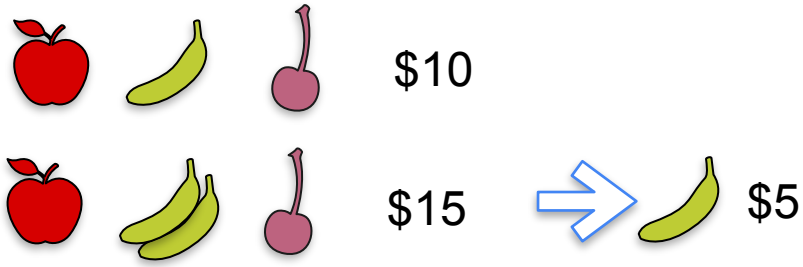

Solution: Systems of equations

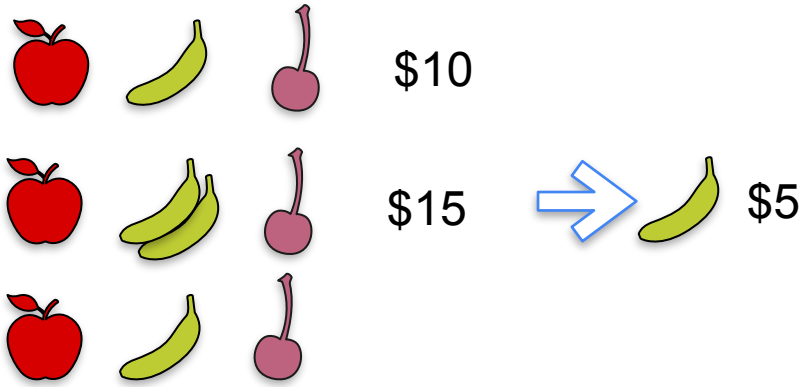

Solution: Systems of equations

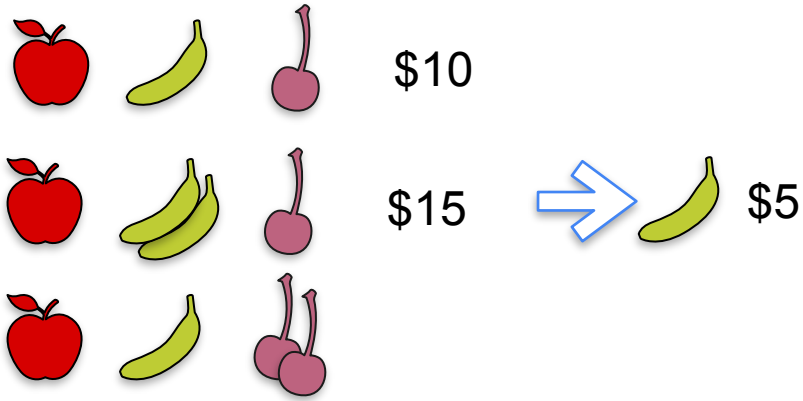

Solution: Systems of equations

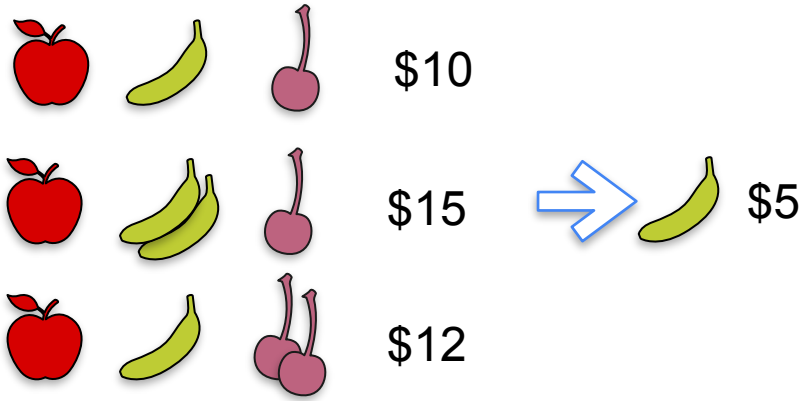

Solution: Systems of equations

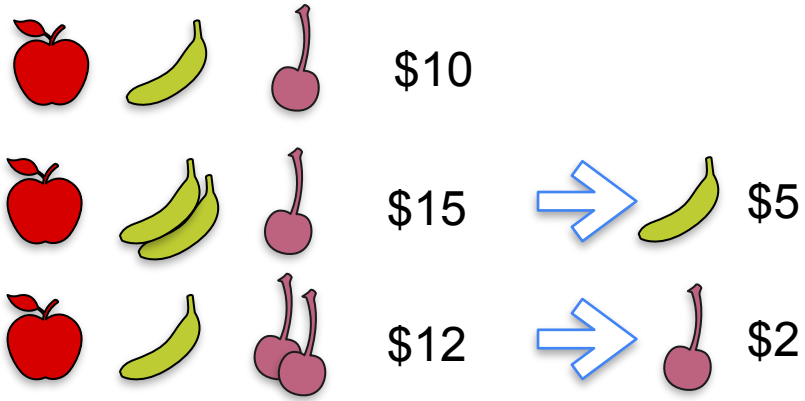

Solution: Systems of equations

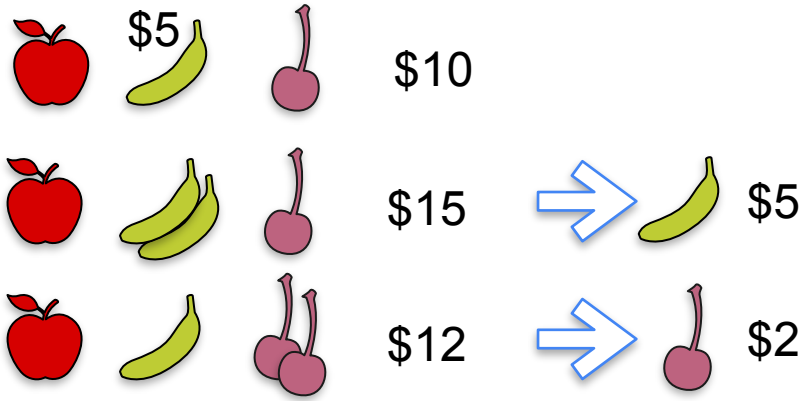

Solution: Systems of equations

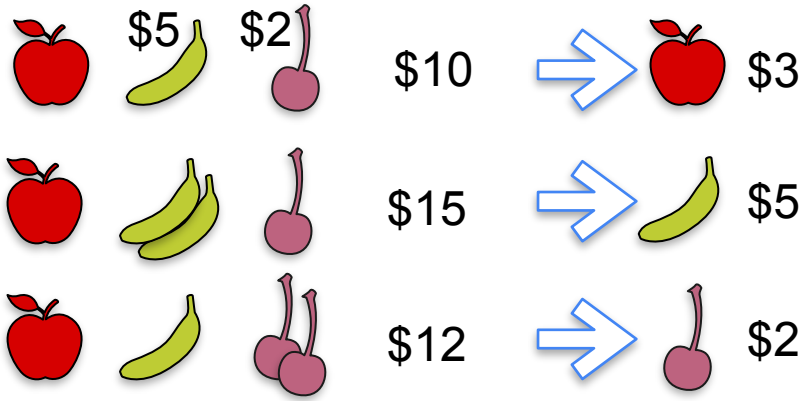

Solution: Systems of equations

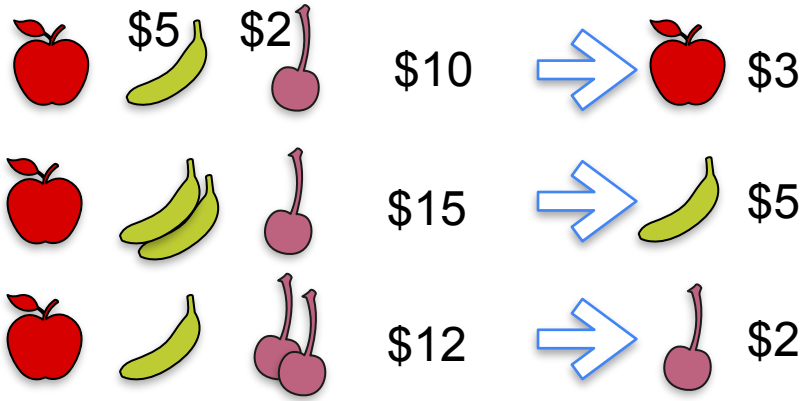

System of equations 1

$$a + b + c = 10$$
$$a + 2b + c = 15$$
$$a + b + 2c = 12$$

Solution: Systems of equations

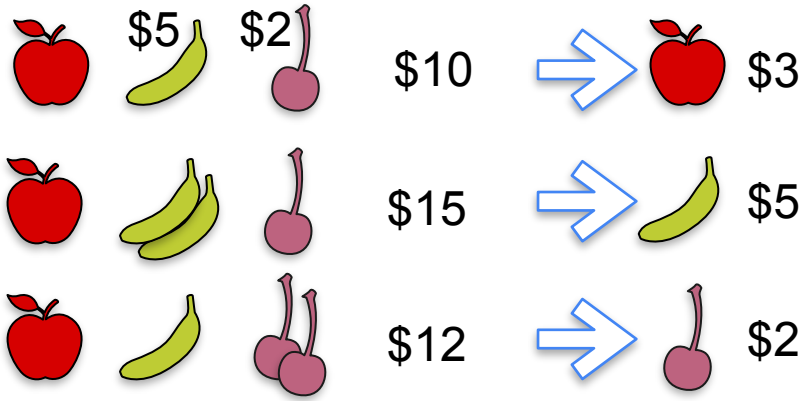

System of equations 1

$$a + b + c = 10$$
$$a + 2b + c = 15$$
$$a + b + 2c = 12$$

Solution

$a = 3$
$b = 5$
$c = 2$

Quiz: More systems of equations

System 2

$$a + b + c = 10$$
$$a + b + 2c = 15$$
$$a + b + 3c = 20$$

System 3

$$a + b + c = 10$$
$$a + b + 2c = 15$$
$$a + b + 3c = 18$$

System 4

$$a + b + c = 10$$
$$2a + 2b + 2c = 20$$
$$3a + 3b + 3c = 30$$

Solutions: More systems of equations

System 2

$$a + b + c = 10$$
$$a + b + 2c = 15$$
$$a + b + 3c = 20$$

System 3

$$a + b + c = 10$$
$$a + b + 2c = 15$$
$$a + b + 3c = 18$$

System 4

$$a + b + c = 10$$
$$2a + 2b + 2c = 20$$
$$3a + 3b + 3c = 30$$

Solutions: More systems of equations

System 2

$$a + b + c = 10$$
$$a + b + 2c = 15$$
$$a + b + 3c = 20$$

Infinitely many sols.

System 3

$$a + b + c = 10$$
$$a + b + 2c = 15$$
$$a + b + 3c = 18$$

System 4

$$a + b + c = 10$$
$$2a + 2b + 2c = 20$$
$$3a + 3b + 3c = 30$$

Solutions: More systems of equations

System 2

$a + b + c = 10$
$a + b + 2c = 15$
$a + b + 3c = 20$

Infinitely many sols.

$c = 5$

System 3

$a + b + c = 10$
$a + b + 2c = 15$
$a + b + 3c = 18$

System 4

$a + b + c = 10$
$2a + 2b + 2c = 20$
$3a + 3b + 3c = 30$

Solutions: More systems of equations

System 2

$a + b + c = 10$
$a + b + 2c = 15$
$a + b + 3c = 20$

Infinitely many sols.

$c = 5$

$a + b = 5$

System 3

$a + b + c = 10$
$a + b + 2c = 15$
$a + b + 3c = 18$

System 4

$a + b + c = 10$
$2a + 2b + 2c = 20$
$3a + 3b + 3c = 30$

Solutions: More systems of equations

System 2

$a + b + c = 10$
$a + b + 2c = 15$
$a + b + 3c = 20$

Infinitely many sols.

$c = 5$

$a + b = 5$

(0,5,5), (1,4,5), (2,3,5), …

System 3

$a + b + c = 10$
$a + b + 2c = 15$
$a + b + 3c = 18$

System 4

$a + b + c = 10$
$2a + 2b + 2c = 20$
$3a + 3b + 3c = 30$

Solutions: More systems of equations

System 2

$a + b + c = 10$
$a + b + 2c = 15$
$a + b + 3c = 20$

Infinitely many sols.

$c = 5$

$a + b = 5$

(0,5,5), (1,4,5), (2,3,5), …

System 3

$a + b + c = 10$
$a + b + 2c = 15$
$a + b + 3c = 18$

No solutions

System 4

$a + b + c = 10$
$2a + 2b + 2c = 20$
$3a + 3b + 3c = 30$

Solutions: More systems of equations

System 2

$a + b + c = 10$
$a + b + 2c = 15$
$a + b + 3c = 20$

Infinitely many sols.

$c = 5$

$a + b = 5$

(0,5,5), (1,4,5), (2,3,5), …

System 3

$a + b + c = 10$
$a + b + 2c = 15$
$a + b + 3c = 18$

No solutions

From 1st and 2nd:
$c = 5$
From 2nd and 3rd:
$c = 3$

System 4

$a + b + c = 10$
$2a + 2b + 2c = 20$
$3a + 3b + 3c = 30$

Solutions: More systems of equations

System 2

$a + b + c = 10$
$a + b + 2c = 15$
$a + b + 3c = 20$

Infinitely many sols.

$c = 5$

$a + b = 5$

(0,5,5), (1,4,5), (2,3,5), …

System 3

$a + b + c = 10$
$a + b + 2c = 15$
$a + b + 3c = 18$

No solutions

From 1st and 2nd:
$c = 5$
From 2nd and 3rd:
$c = 3$

System 4

$a + b + c = 10$
$2a + 2b + 2c = 20$
$3a + 3b + 3c = 30$

Infinitely many solutions

Solutions: More systems of equations

System 2

$a + b + c = 10$
$a + b + 2c = 15$
$a + b + 3c = 20$

Infinitely many sols.

$c = 5$

$a + b = 5$

(0,5,5), (1,4,5), (2,3,5), …

System 3

$a + b + c = 10$
$a + b + 2c = 15$
$a + b + 3c = 18$

No solutions

From 1st and 2nd:
$c = 5$
From 2nd and 3rd:
$c = 3$

System 4

$a + b + c = 10$
$2a + 2b + 2c = 20$
$3a + 3b + 3c = 30$

Infinitely many solutions

Any 3 numbers that add to 10 work.
(0,0,10), (2,7,1), …

DeepLearning.AI

System of Linear Equations

Singular vs non-singular matrices

Constants don’t matter for singularity

System 1

$a + b + c = 10$
$a + 2b + c = 15$
$a + b + 2c = 12$

System 2

$a + b + c = 10$
$a + b + 2c = 15$
$a + b + 3c = 20$

System 3

$a + b + c = 10$
$a + b + 2c = 15$
$a + b + 3c = 18$

System 4

$a + b + c = 10$
$2a + 2b + 2c = 15$
$3a + 3b + 3c = 20$

Constants don’t matter for singularity

System 1

$a + b + c = 10$
$a + 2b + c = 15$
$a + b + 2c = 12$

System 2

$a + b + c = 10$
$a + b + 2c = 15$
$a + b + 3c = 20$

System 3

$a + b + c = 10$
$a + b + 2c = 15$
$a + b + 3c = 18$

System 4

$a + b + c = 10$
$2a + 2b + 2c = 15$
$3a + 3b + 3c = 20$

Unique solution

Constants don’t matter for singularity

System 1

$a + b + c = 10$
$a + 2b + c = 15$
$a + b + 2c = 12$

Unique solution

System 2

$a + b + c = 10$
$a + b + 2c = 15$
$a + b + 3c = 20$

Infinite solutions

System 3

$a + b + c = 10$
$a + b + 2c = 15$
$a + b + 3c = 18$

System 4

$a + b + c = 10$
$2a + 2b + 2c = 15$
$3a + 3b + 3c = 20$

Constants don’t matter for singularity

System 1

$a + b + c = 10$
$a + 2b + c = 15$
$a + b + 2c = 12$

Unique solution

System 2

$a + b + c = 10$
$a + b + 2c = 15$
$a + b + 3c = 20$

Infinite solutions

System 3

$a + b + c = 10$
$a + b + 2c = 15$
$a + b + 3c = 18$

No solutions

System 4

$a + b + c = 10$
$2a + 2b + 2c = 15$
$3a + 3b + 3c = 20$

Constants don’t matter for singularity

System 1

$a + b + c = 10$
$a + 2b + c = 15$
$a + b + 2c = 12$

Unique solution

System 2

$a + b + c = 10$
$a + b + 2c = 15$
$a + b + 3c = 20$

Infinite solutions

System 3

$a + b + c = 10$
$a + b + 2c = 15$
$a + b + 3c = 18$

No solutions

System 4

$a + b + c = 10$
$2a + 2b + 2c = 15$
$3a + 3b + 3c = 20$

Infinite solutions

Constants don’t matter for singularity

System 1	System 2	System 3	System 4
$a + b + c = 10$	$a + b + c = 10$	$a + b + c = 10$	$a + b + c = 10$
$a + 2b + c = 15$	$a + b + 2c = 15$	$a + b + 2c = 15$	$2a + 2b + 2c = 15$
$a + b + 2c = 12$	$a + b + 3c = 20$	$a + b + 3c = 18$	$3a + 3b + 3c = 20$
Unique solution	**Infinite solutions**	**No solutions**	**Infinite solutions**

Complete

Constants don’t matter for singularity

System 1	System 2	System 3	System 4
$a + b + c = 10$	$a + b + c = 10$	$a + b + c = 10$	$a + b + c = 10$
$a + 2b + c = 15$	$a + b + 2c = 15$	$a + b + 2c = 15$	$2a + 2b + 2c = 15$
$a + b + 2c = 12$	$a + b + 3c = 20$	$a + b + 3c = 18$	$3a + 3b + 3c = 20$
Unique solution	**Infinite solutions**	**No solutions**	**Infinite solutions**
Complete	**Redundant**		

Constants don’t matter for singularity

System 1	System 2	System 3	System 4
$a + b + c = 10$	$a + b + c = 10$	$a + b + c = 10$	$a + b + c = 10$
$a + 2b + c = 15$	$a + b + 2c = 15$	$a + b + 2c = 15$	$2a + 2b + 2c = 15$
$a + b + 2c = 12$	$a + b + 3c = 20$	$a + b + 3c = 18$	$3a + 3b + 3c = 20$
Unique solution	**Infinite solutions**	**No solutions**	**Infinite solutions**
Complete	**Redundant**	**Contradictory**	

Constants don’t matter for singularity

System 1	System 2	System 3	System 4
$a + b + c = 10$	$a + b + c = 10$	$a + b + c = 10$	$a + b + c = 10$
$a + 2b + c = 15$	$a + b + 2c = 15$	$a + b + 2c = 15$	$2a + 2b + 2c = 15$
$a + b + 2c = 12$	$a + b + 3c = 20$	$a + b + 3c = 18$	$3a + 3b + 3c = 20$
Unique solution	**Infinite solutions**	**No solutions**	**Infinite solutions**
Complete	**Redundant**	**Contradictory**	**Redundant**

Constants don’t matter for singularity

System 1	System 2	System 3	System 4
$a + b + c = 10$	$a + b + c = 10$	$a + b + c = 10$	$a + b + c = 10$
$a + 2b + c = 15$	$a + b + 2c = 15$	$a + b + 2c = 15$	$2a + 2b + 2c = 15$
$a + b + 2c = 12$	$a + b + 3c = 20$	$a + b + 3c = 18$	$3a + 3b + 3c = 20$
Unique solution	**Infinite solutions**	**No solutions**	**Infinite solutions**
Complete	**Redundant**	**Contradictory**	**Redundant**
Non-singular			

Constants don’t matter for singularity

System 1	System 2	System 3	System 4
$a + b + c = 10$	$a + b + c = 10$	$a + b + c = 10$	$a + b + c = 10$
$a + 2b + c = 15$	$a + b + 2c = 15$	$a + b + 2c = 15$	$2a + 2b + 2c = 15$
$a + b + 2c = 12$	$a + b + 3c = 20$	$a + b + 3c = 18$	$3a + 3b + 3c = 20$
Unique solution	**Infinite solutions**	**No solutions**	**Infinite solutions**
Complete	**Redundant**	**Contradictory**	**Redundant**
Non-singular	**Singular**		

Constants don’t matter for singularity

System 1	System 2	System 3	System 4
$a + b + c = 10$	$a + b + c = 10$	$a + b + c = 10$	$a + b + c = 10$
$a + 2b + c = 15$	$a + b + 2c = 15$	$a + b + 2c = 15$	$2a + 2b + 2c = 15$
$a + b + 2c = 12$	$a + b + 3c = 20$	$a + b + 3c = 18$	$3a + 3b + 3c = 20$
Unique solution	**Infinite solutions**	**No solutions**	**Infinite solutions**
Complete	**Redundant**	**Contradictory**	**Redundant**
Non-singular	**Singular**	**Singular**	

Constants don’t matter for singularity

System 1	System 2	System 3	System 4
$a + b + c = 10$	$a + b + c = 10$	$a + b + c = 10$	$a + b + c = 10$
$a + 2b + c = 15$	$a + b + 2c = 15$	$a + b + 2c = 15$	$2a + 2b + 2c = 15$
$a + b + 2c = 12$	$a + b + 3c = 20$	$a + b + 3c = 18$	$3a + 3b + 3c = 20$
Unique solution	**Infinite solutions**	**No solutions**	**Infinite solutions**
Complete	**Redundant**	**Contradictory**	**Redundant**
Non-singular	**Singular**	**Singular**	**Singular**

Constants don’t matter for singularity

System 1

$$a + b + c = 10$$
$$a + 2b + c = 15$$
$$a + b + 2c = 12$$

$$\downarrow$$

$$a + b + c = 0$$
$$a + 2b + c = 0$$
$$a + b + 2c = 0$$

System 2

$$a + b + c = 10$$
$$a + b + 2c = 15$$
$$a + b + 3c = 20$$

$$\downarrow$$

$$a + b + c = 0$$
$$a + b + 2c = 0$$
$$a + b + 3c = 0$$

System 3

$$a + b + c = 10$$
$$a + b + 2c = 15$$
$$a + b + 3c = 18$$

$$\downarrow$$

$$a + b + c = 0$$
$$a + b + 2c = 0$$
$$a + b + 3c = 0$$

System 4

$$a + b + c = 10$$
$$2a + 2b + 2c = 20$$
$$3a + 3b + 3c = 30$$

$$\downarrow$$

$$a + b + c = 0$$
$$2a + 2b + 2c = 0$$
$$3a + 3b + 3c = 0$$

Constants don’t matter for singularity

System 1

$a + b + c = 0$
$a + 2b + c = 0$
$a + b + 2c = 0$

System 2

$a + b + c = 0$
$a + b + 2c = 0$
$a + b + 3c = 0$

System 3

$a + b + c = 0$
$a + b + 2c = 0$
$a + b + 3c = 0$

System 4

$a + b + c = 0$
$2a + 2b + 2c = 0$
$3a + 3b + 3c = 0$

Constants don’t matter for singularity

System 1

$a + b + c = 0$
$a + 2b + c = 0$
$a + b + 2c = 0$

Unique solution:
$a = 0$
$b = 0$
$c = 0$

System 2

$a + b + c = 0$
$a + b + 2c = 0$
$a + b + 3c = 0$

System 3

$a + b + c = 0$
$a + b + 2c = 0$
$a + b + 3c = 0$

System 4

$a + b + c = 0$
$2a + 2b + 2c = 0$
$3a + 3b + 3c = 0$

Constants don’t matter for singularity

System 1

$a + b + c = 0$
$a + 2b + c = 0$
$a + b + 2c = 0$

Unique solution:
$a = 0$
$b = 0$
$c = 0$

Complete

Non-singular

System 2

$a + b + c = 0$
$a + b + 2c = 0$
$a + b + 3c = 0$

System 3

$a + b + c = 0$
$a + b + 2c = 0$
$a + b + 3c = 0$

System 4

$a + b + c = 0$
$2a + 2b + 2c = 0$
$3a + 3b + 3c = 0$

Constants don’t matter for singularity

System 1

$a + b + c = 0$
$a + 2b + c = 0$
$a + b + 2c = 0$

System 2

$a + b + c = 0$
$a + b + 2c = 0$
$a + b + 3c = 0$

System 3

$a + b + c = 0$
$a + b + 2c = 0$
$a + b + 3c = 0$

System 4

$a + b + c = 0$
$2a + 2b + 2c = 0$
$3a + 3b + 3c = 0$

Unique solution:
$a = 0$
$b = 0$
$c = 0$

Complete

Non-singular

Infinite solutions:
$c = 0$
$a + b = 0$
(i.e., $a = -b$)

Constants don’t matter for singularity

System 1

$a + b + c = 0$
$a + 2b + c = 0$
$a + b + 2c = 0$

System 2

$a + b + c = 0$
$a + b + 2c = 0$
$a + b + 3c = 0$

System 3

$a + b + c = 0$
$a + b + 2c = 0$
$a + b + 3c = 0$

System 4

$a + b + c = 0$
$2a + 2b + 2c = 0$
$3a + 3b + 3c = 0$

Unique solution:
$a = 0$
$b = 0$
$c = 0$

Complete

Non-singular

Infinite solutions:
$c = 0$
$a + b = 0$
(i.e., $a = -b$)

Redundant

Singular

Constants don’t matter for singularity

System 1

$$a + b + c = 0$$
$$a + 2b + c = 0$$
$$a + b + 2c = 0$$

Unique solution:
$a = 0$
$b = 0$
$c = 0$

Complete

Non-singular

System 2

$$a + b + c = 0$$
$$a + b + 2c = 0$$
$$a + b + 3c = 0$$

Infinite solutions:
$c = 0$
$a + b = 0$
(i.e., $a = -b$)

Redundant

Singular

System 3

$$a + b + c = 0$$
$$a + b + 2c = 0$$
$$a + b + 3c = 0$$

System 4

$$a + b + c = 0$$
$$2a + 2b + 2c = 0$$
$$3a + 3b + 3c = 0$$

Infinite solutions:
$a + b + c = 0$
(i.e., $c = - a - b$)

Constants don’t matter for singularity

System 1

$a + b + c = 0$
$a + 2b + c = 0$
$a + b + 2c = 0$

Unique solution:
$a = 0$
$b = 0$
$c = 0$

Complete

Non-singular

System 2

$a + b + c = 0$
$a + b + 2c = 0$
$a + b + 3c = 0$

Infinite solutions:
$c = 0$
$a + b = 0$
(i.e., $a = -b$)

Redundant

Singular

System 3

$a + b + c = 0$
$a + b + 2c = 0$
$a + b + 3c = 0$

System 4

$a + b + c = 0$
$2a + 2b + 2c = 0$
$3a + 3b + 3c = 0$

Infinite solutions:
$a + b + c = 0$
(i.e., $c = - a - b$)

Redundant

Singular

Constants don’t matter for singularity

System 1

$a + b + c = 0$
$a + 2b + c = 0$
$a + b + 2c = 0$

System 2

$a + b + c = 0$
$a + b + 2c = 0$
$a + b + 3c = 0$

System 3

$a + b + c = 0$
$a + b + 2c = 0$
$a + b + 3c = 0$

System 4

$a + b + c = 0$
$2a + 2b + 2c = 0$
$3a + 3b + 3c = 0$

Constants don’t matter for singularity

System 1

$a + b + c = 0$
$a + 2b + c = 0$
$a + b + 2c = 0$

1	1	1
1	2	1
1	1	2

System 2

$a + b + c = 0$
$a + b + 2c = 0$
$a + b + 3c = 0$

System 3

$a + b + c = 0$
$a + b + 2c = 0$
$a + b + 3c = 0$

System 4

$a + b + c = 0$
$2a + 2b + 2c = 0$
$3a + 3b + 3c = 0$

Constants don’t matter for singularity

System 1

$a + b + c = 0$
$a + 2b + c = 0$
$a + b + 2c = 0$

1	1	1
1	2	1
1	1	2

System 2

$a + b + c = 0$
$a + b + 2c = 0$
$a + b + 3c = 0$

1	1	1
1	1	2
1	1	3

System 3

$a + b + c = 0$
$a + b + 2c = 0$
$a + b + 3c = 0$

System 4

$a + b + c = 0$
$2a + 2b + 2c = 0$
$3a + 3b + 3c = 0$

Constants don’t matter for singularity

System 1

$a + b + c = 0$
$a + 2b + c = 0$
$a + b + 2c = 0$

1	1	1
1	2	1
1	1	2

System 2

$a + b + c = 0$
$a + b + 2c = 0$
$a + b + 3c = 0$

1	1	1
1	1	2
1	1	3

System 3

$a + b + c = 0$
$a + b + 2c = 0$
$a + b + 3c = 0$

System 4

$a + b + c = 0$
$2a + 2b + 2c = 0$
$3a + 3b + 3c = 0$

1	1	1
2	2	2
3	3	3

Constants don’t matter for singularity

System 1

$a + b + c = 0$
$a + 2b + c = 0$
$a + b + 2c = 0$

1	1	1
1	2	1
1	1	2

Non-singular

System 2

$a + b + c = 0$
$a + b + 2c = 0$
$a + b + 3c = 0$

1	1	1
1	1	2
1	1	3

System 3

$a + b + c = 0$
$a + b + 2c = 0$
$a + b + 3c = 0$

System 4

$a + b + c = 0$
$2a + 2b + 2c = 0$
$3a + 3b + 3c = 0$

1	1	1
2	2	2
3	3	3

Constants don’t matter for singularity

System 1

$a + b + c = 0$
$a + 2b + c = 0$
$a + b + 2c = 0$

1	1	1
1	2	1
1	1	2

Non-singular

System 2

$a + b + c = 0$
$a + b + 2c = 0$
$a + b + 3c = 0$

System 3

$a + b + c = 0$
$a + b + 2c = 0$
$a + b + 3c = 0$

1	1	1
1	1	2
1	1	3

Singular

System 4

$a + b + c = 0$
$2a + 2b + 2c = 0$
$3a + 3b + 3c = 0$

1	1	1
2	2	2
3	3	3

Constants don’t matter for singularity

System 1

$a + b + c = 0$
$a + 2b + c = 0$
$a + b + 2c = 0$

1	1	1
1	2	1
1	1	2

Non-singular

System 2

$a + b + c = 0$
$a + b + 2c = 0$
$a + b + 3c = 0$

System 3

$a + b + c = 0$
$a + b + 2c = 0$
$a + b + 3c = 0$

1	1	1
1	1	2
1	1	3

Singular

System 4

$a + b + c = 0$
$2a + 2b + 2c = 0$
$3a + 3b + 3c = 0$

1	1	1
2	2	2
3	3	3

Singular

DeepLearning.AI

System of Linear Equations

System of equations as planes (3x3)

Linear equation in 2 variables -> Line

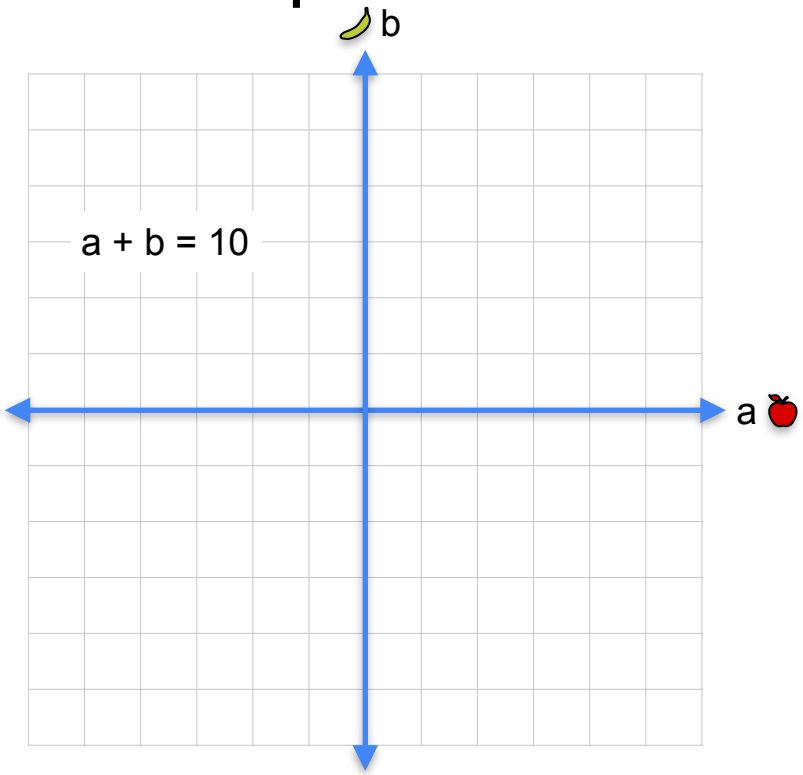

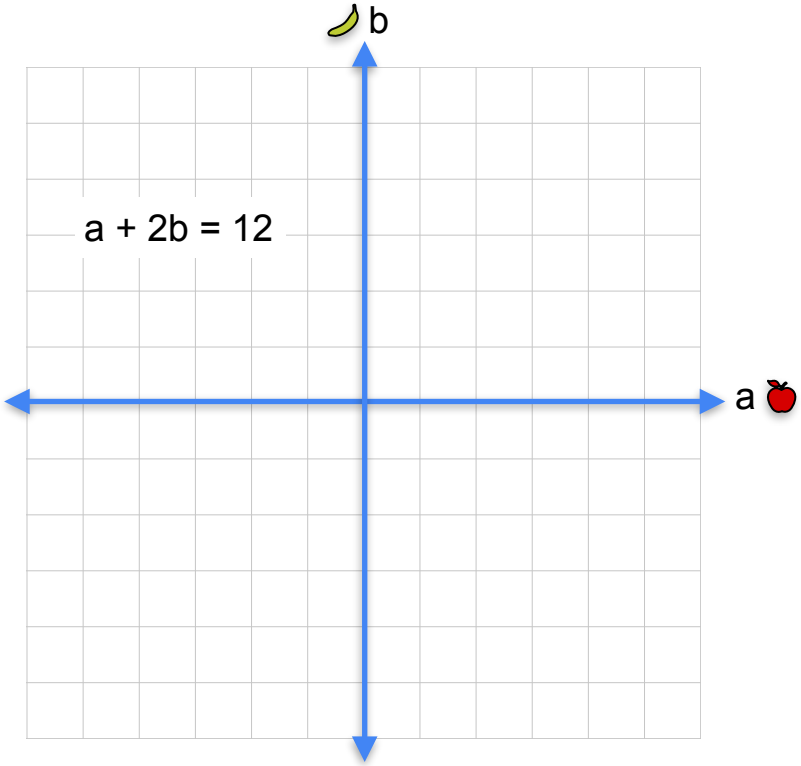

Linear equation in 2 variables -> Line

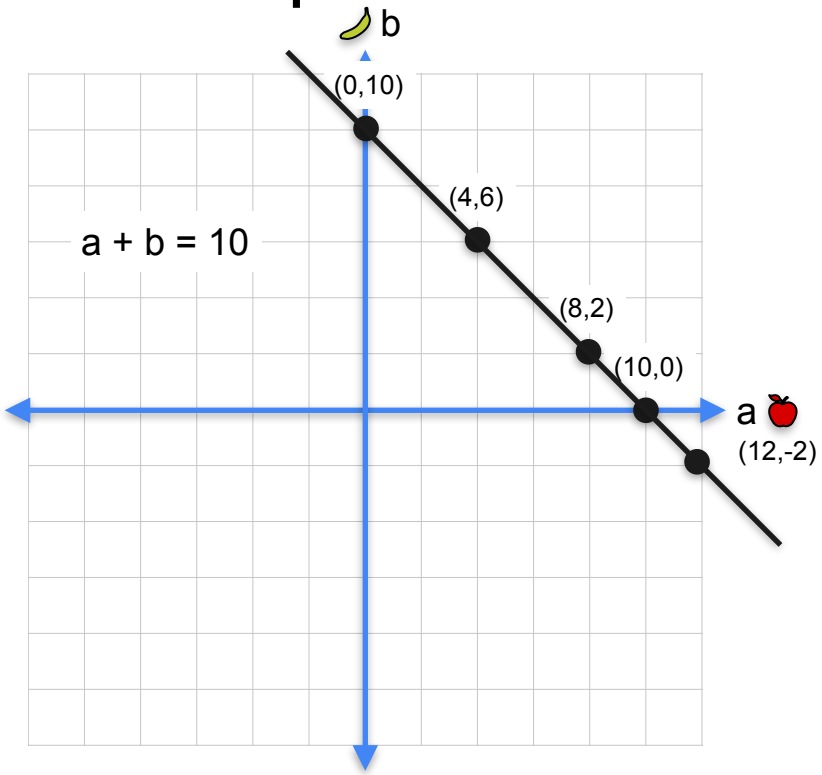

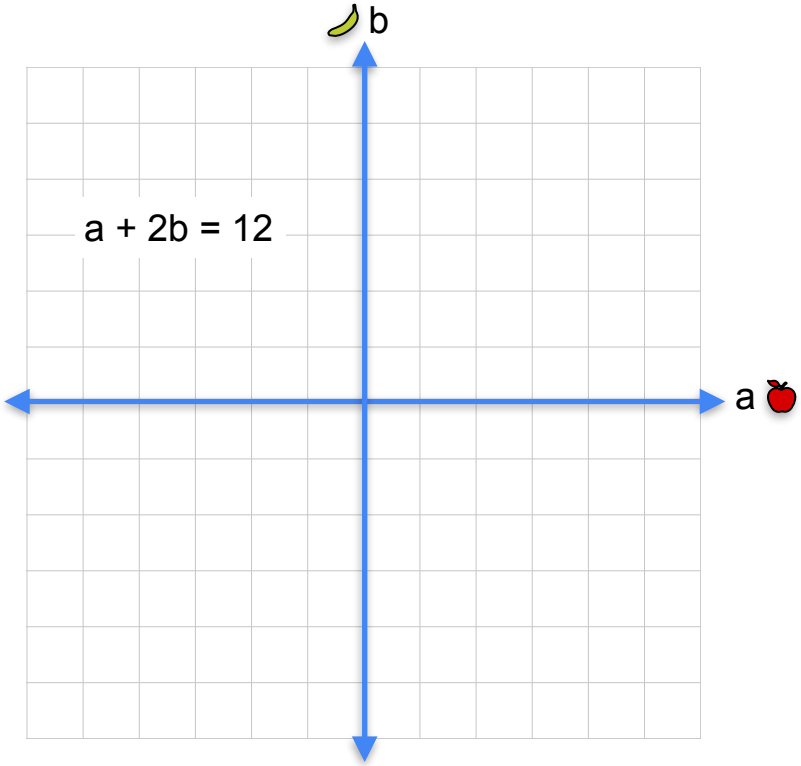

Linear equation in 2 variables -> Line

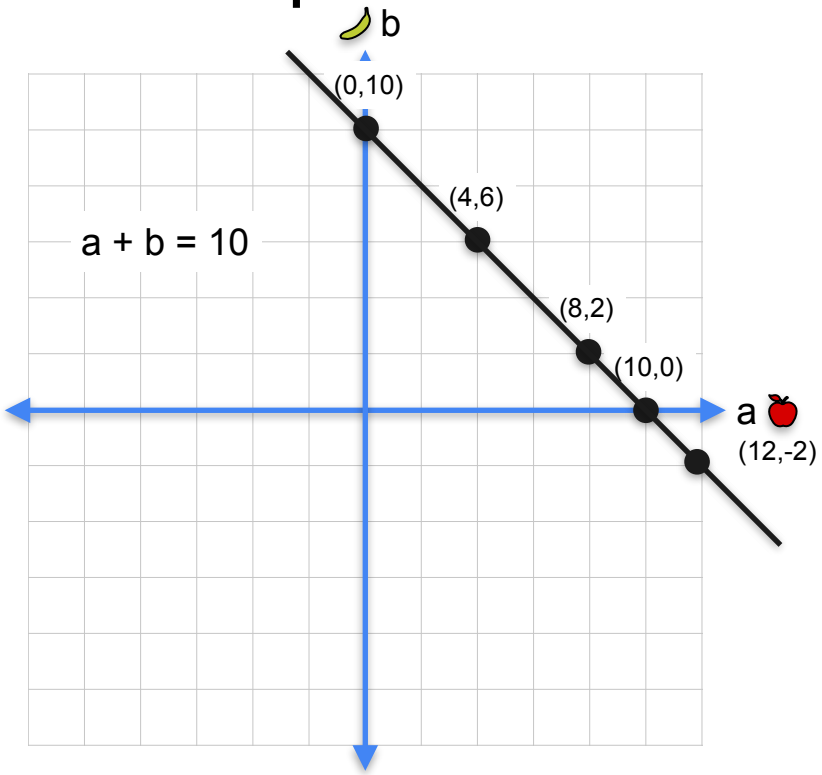

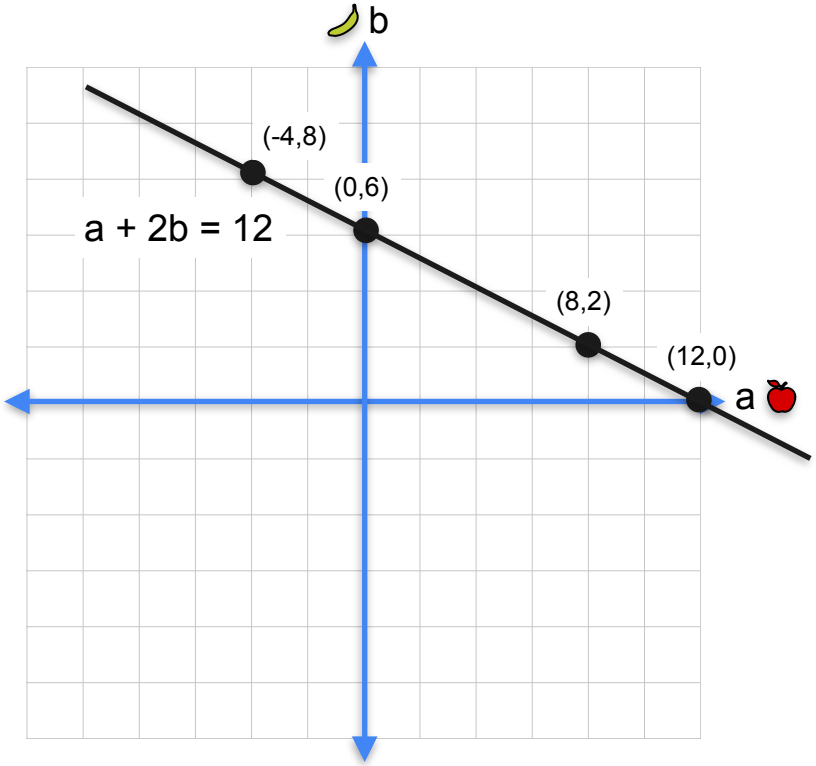

Linear equation in 3 variables -> Plane

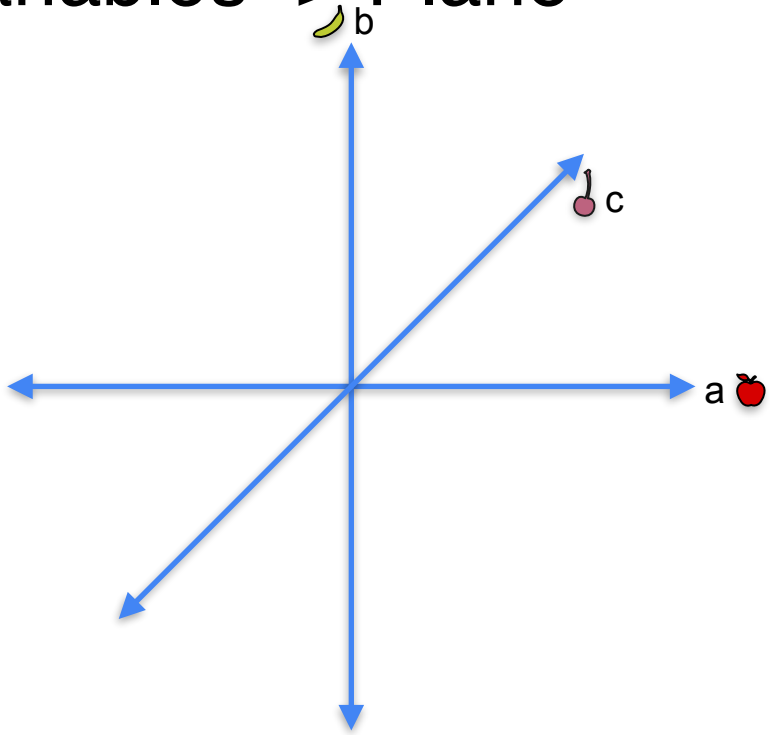

$a + b + c = 1$

Linear equation in 3 variables -> Plane

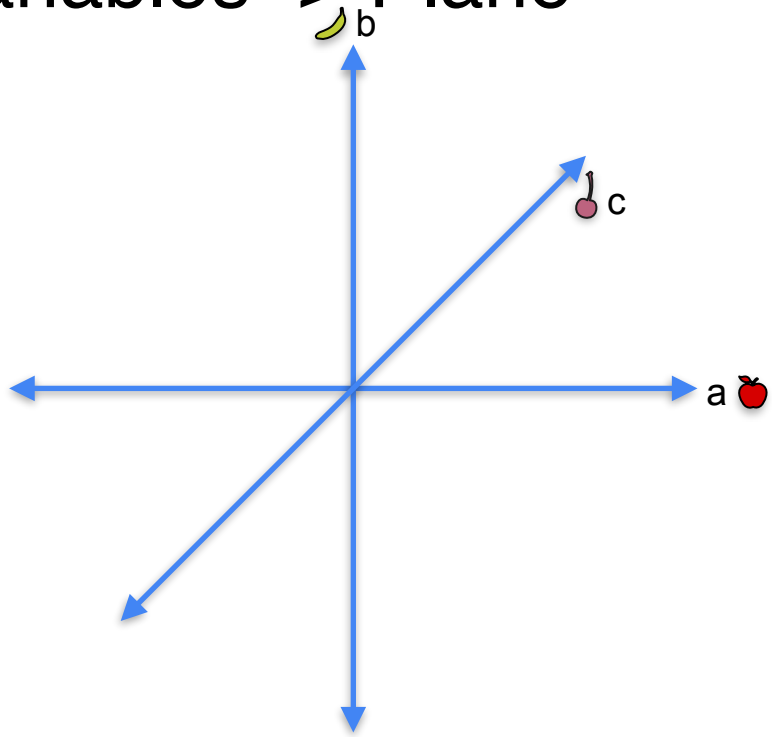

$a + b + c = 1$

$1 + 0 + 0 = 1$

Linear equation in 3 variables -> Plane

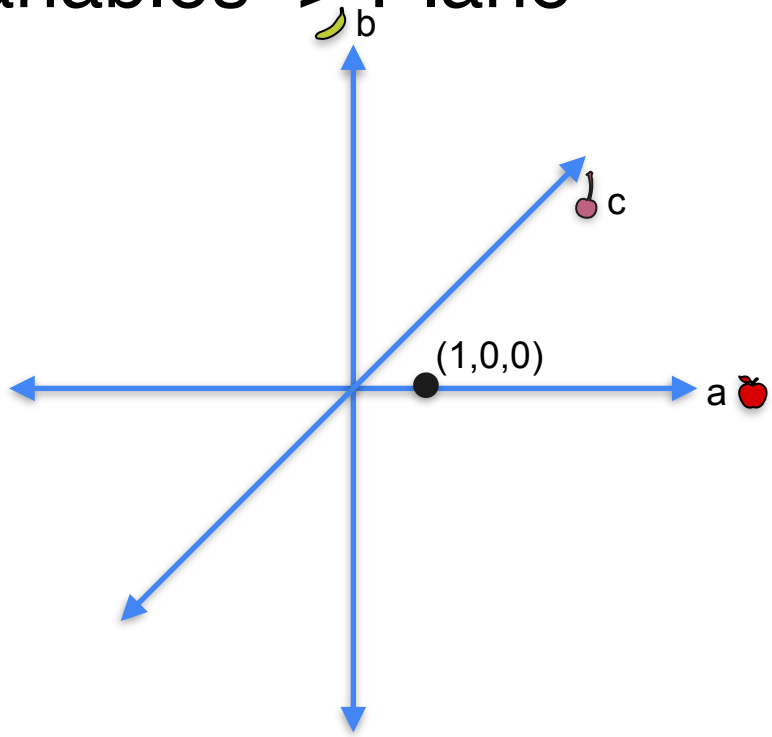

$a + b + c = 1$

$1 + 0 + 0 = 1$

Linear equation in 3 variables -> Plane

$a + b + c = 1$

$1 + 0 + 0 = 1$

$0 + 1 + 0 = 1$

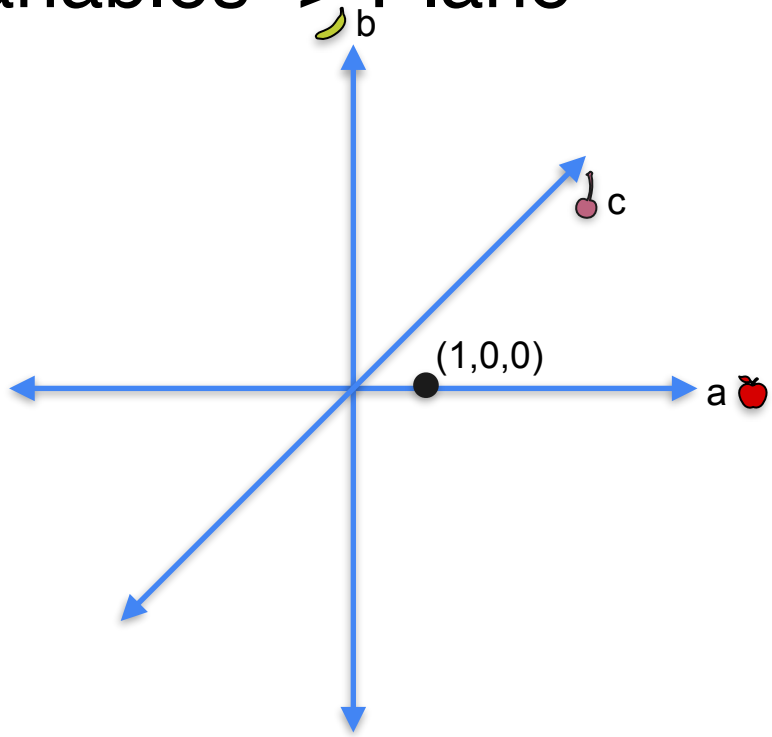

Linear equation in 3 variables -> Plane

$a + b + c = 1$

$1 + 0 + 0 = 1$

$0 + 1 + 0 = 1$

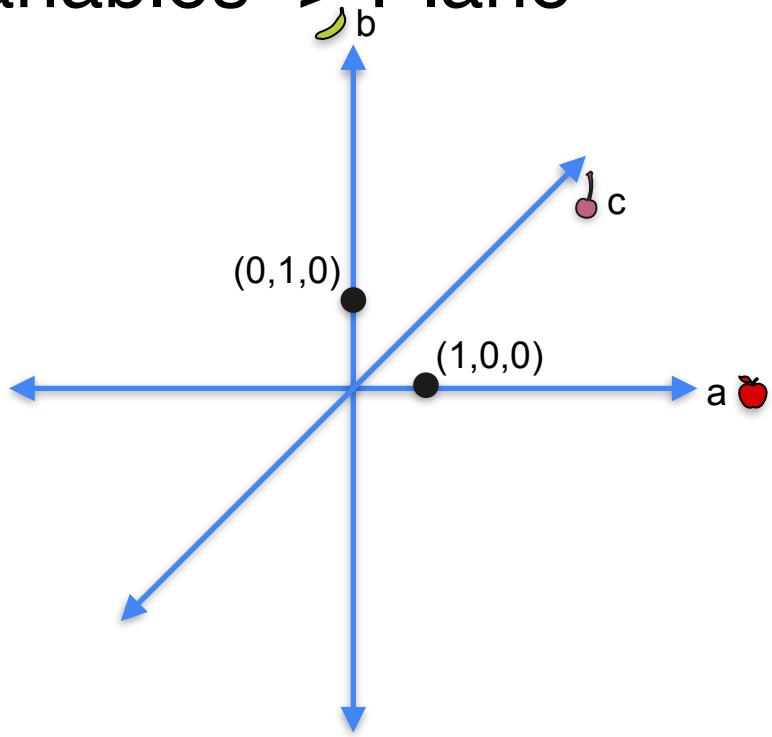

Linear equation in 3 variables -> Plane

$a + b + c = 1$

$1 + 0 + 0 = 1$

$0 + 1 + 0 = 1$

$0 + 0 + 1 = 1$

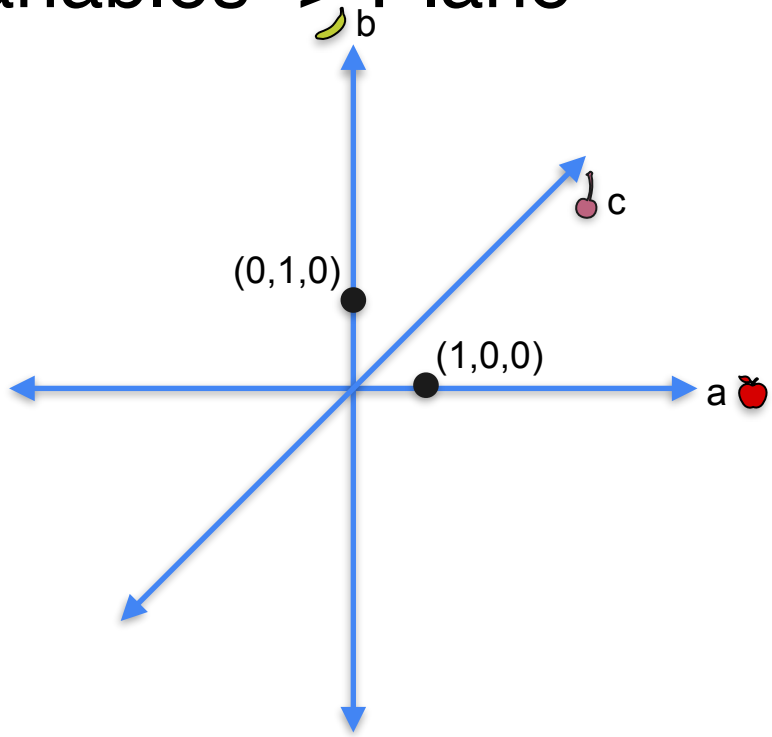

Linear equation in 3 variables -> Plane

$a + b + c = 1$

$1 + 0 + 0 = 1$

$0 + 1 + 0 = 1$

$0 + 0 + 1 = 1$

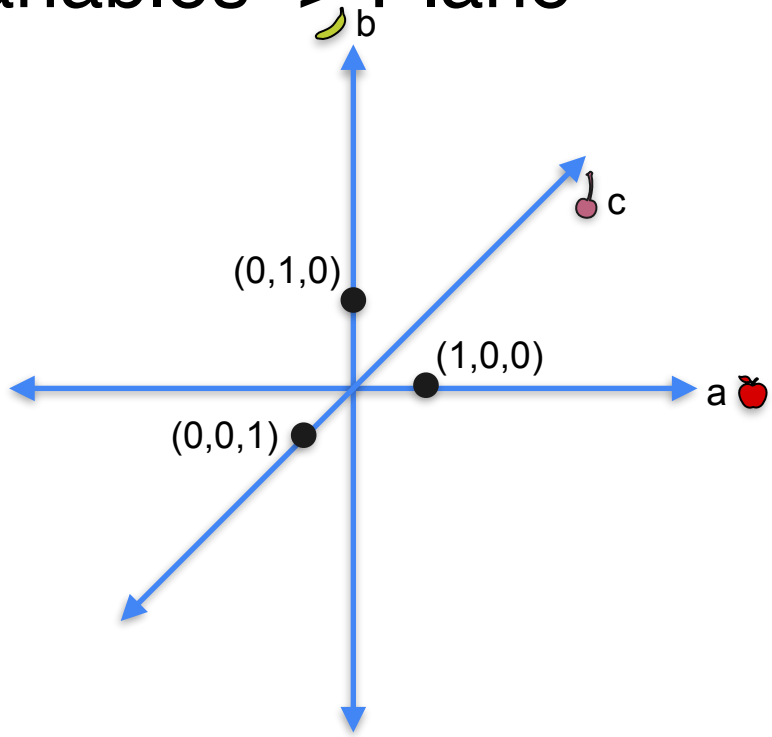

Linear equation in 3 variables -> Plane

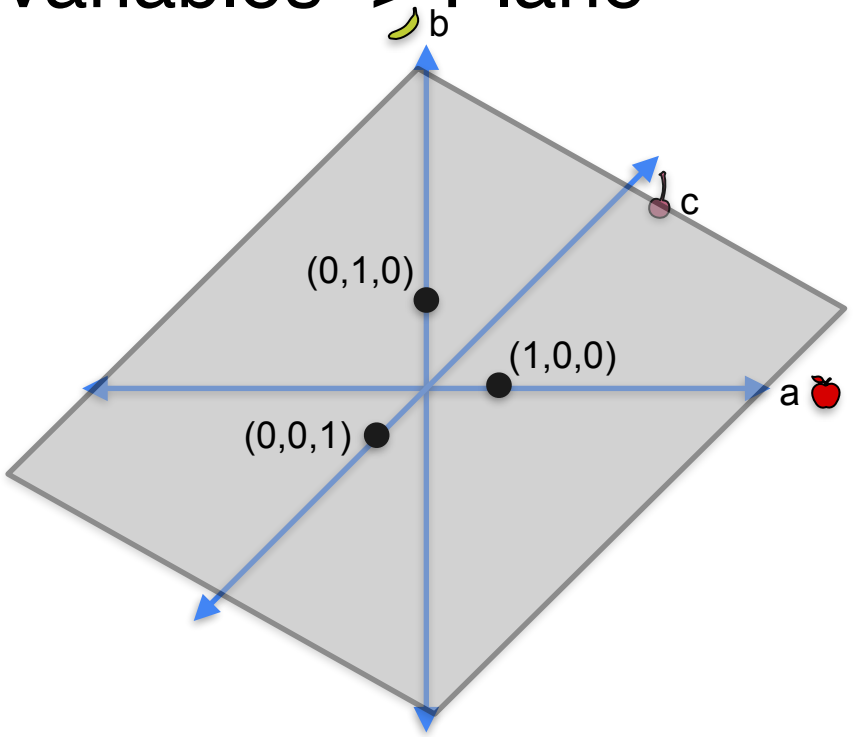

$a + b + c = 1$

$1 + 0 + 0 = 1$

$0 + 1 + 0 = 1$

$0 + 0 + 1 = 1$

Linear equation in 3 variables -> Plane

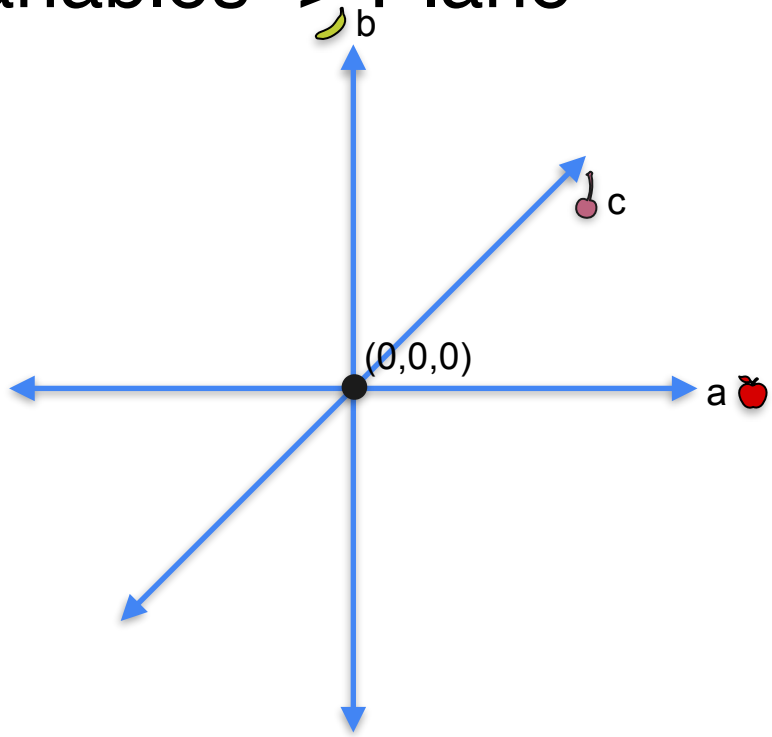

$3a - 5b + 2c = \mathbf{0}$

Linear equation in 3 variables -> Plane

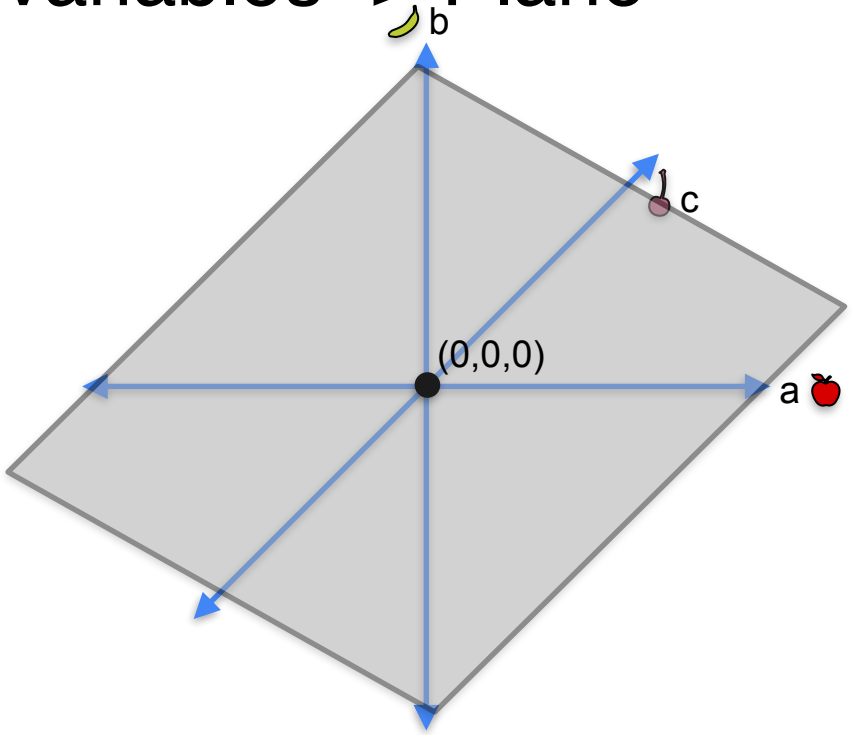

$3a - 5b + 2c = \mathbf{0}$

Linear equation in 3 variables -> Plane

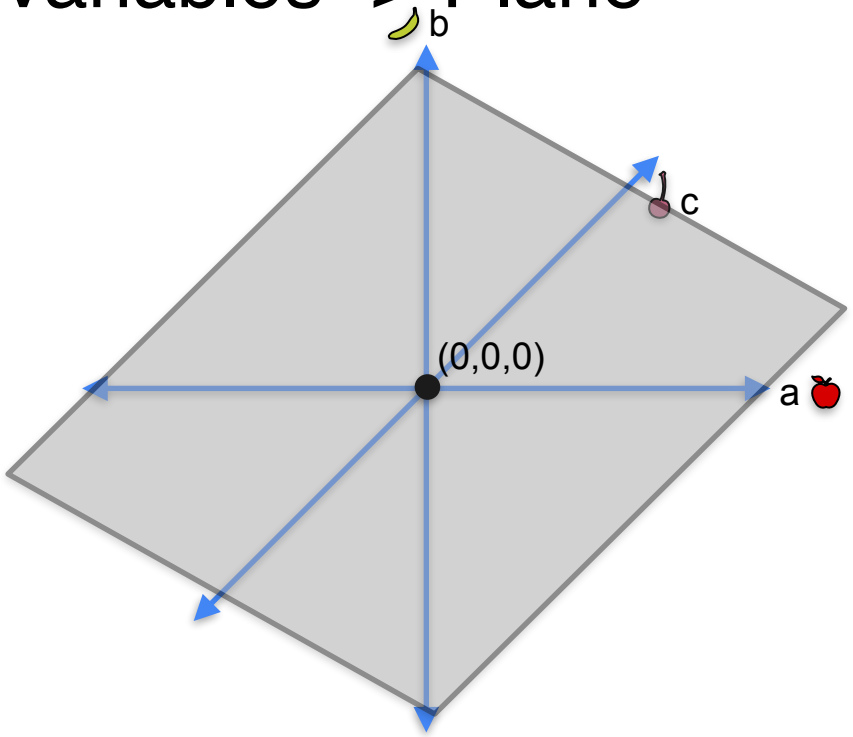

$3a - 5b + 2c = \mathbf{0}$

$3(0) + 5(0) + 2(0) = \mathbf{0}$

System 1

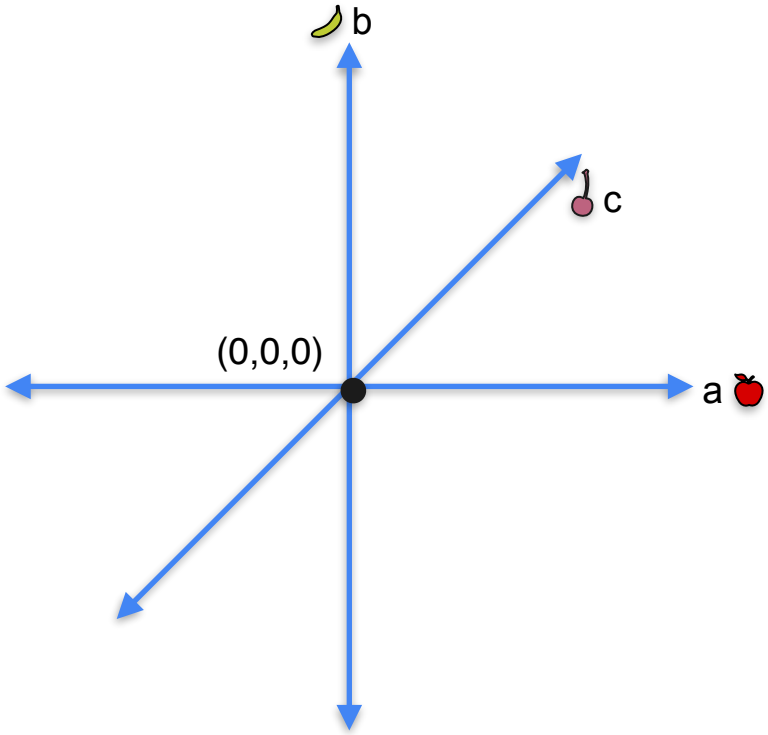

System 1

- $a + b + c = 0$
- $a + 2b + c = 0$
- $a + b + 2c = 0$

System 1

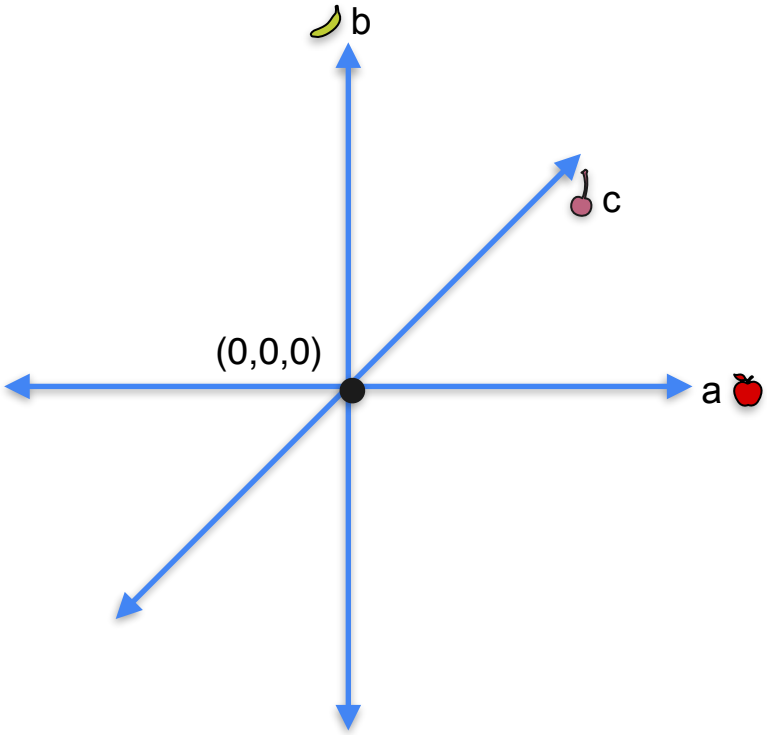

System 1

- $a + b + c = 0$
- $a + 2b + c = 0$
- $a + b + 2c = 0$

System 1

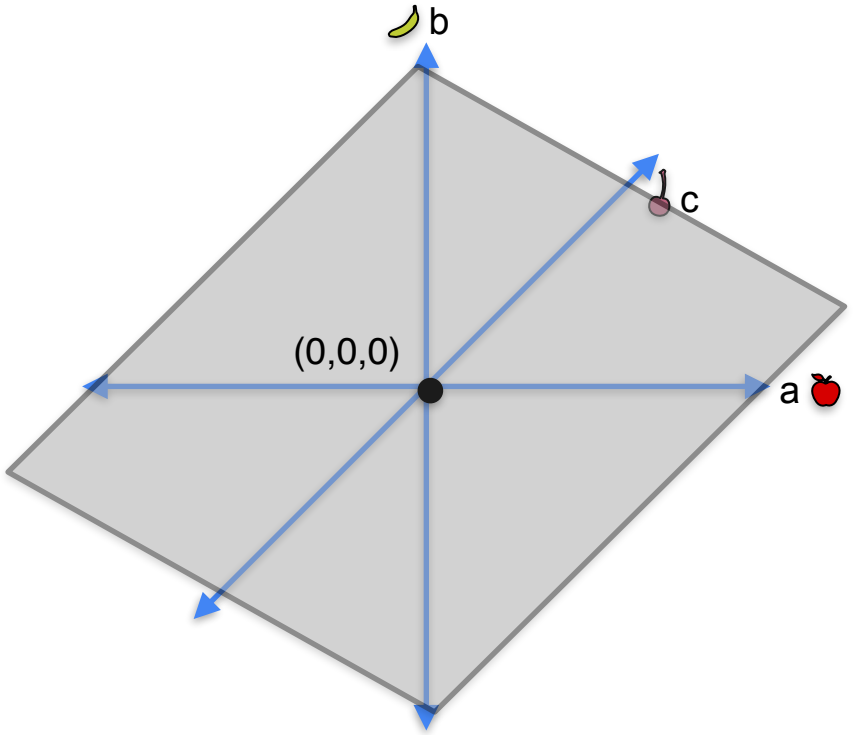

System 1

- $a + b + c = 0$
- $a + 2b + c = 0$
- $a + b + 2c = 0$

System 1

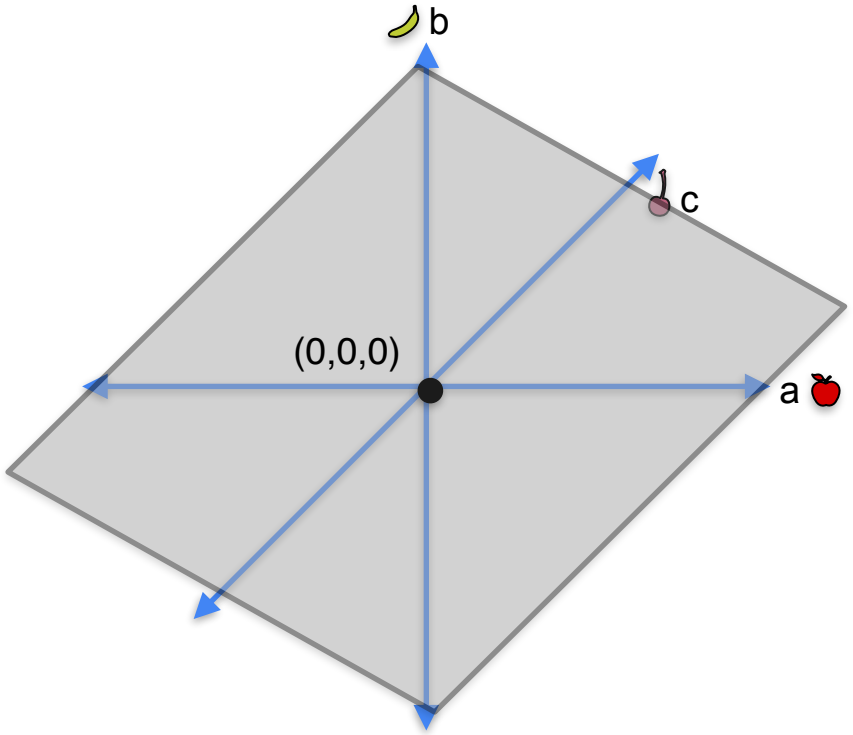

System 1

- $a + b + c = 0$
- $a + 2b + c = 0$
- $a + b + 2c = 0$

System 1

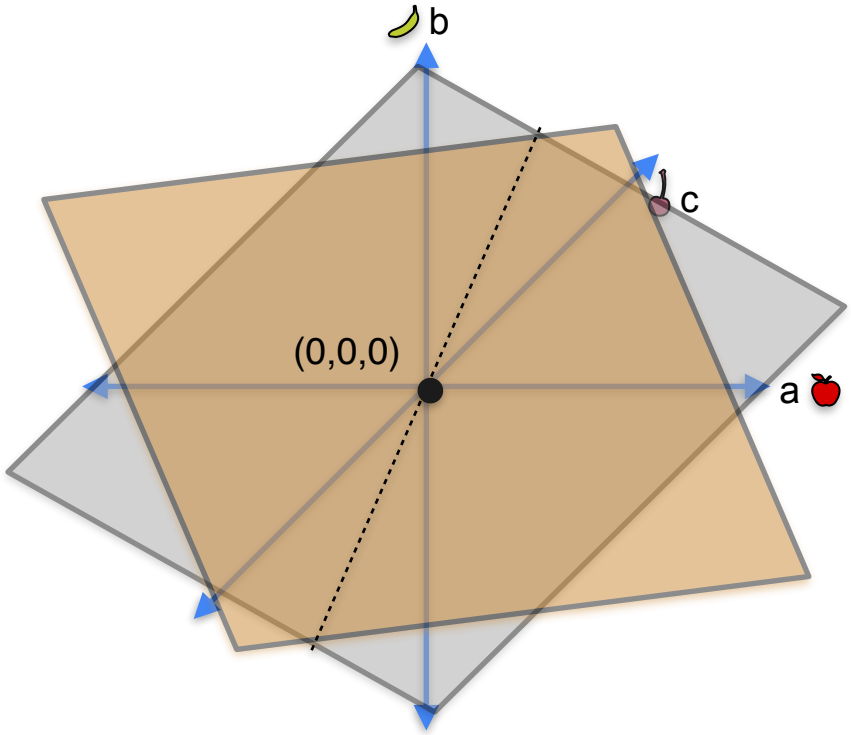

System 1

- $a + b + c = 0$
- $a + 2b + c = 0$
- $a + b + 2c = 0$

System 1

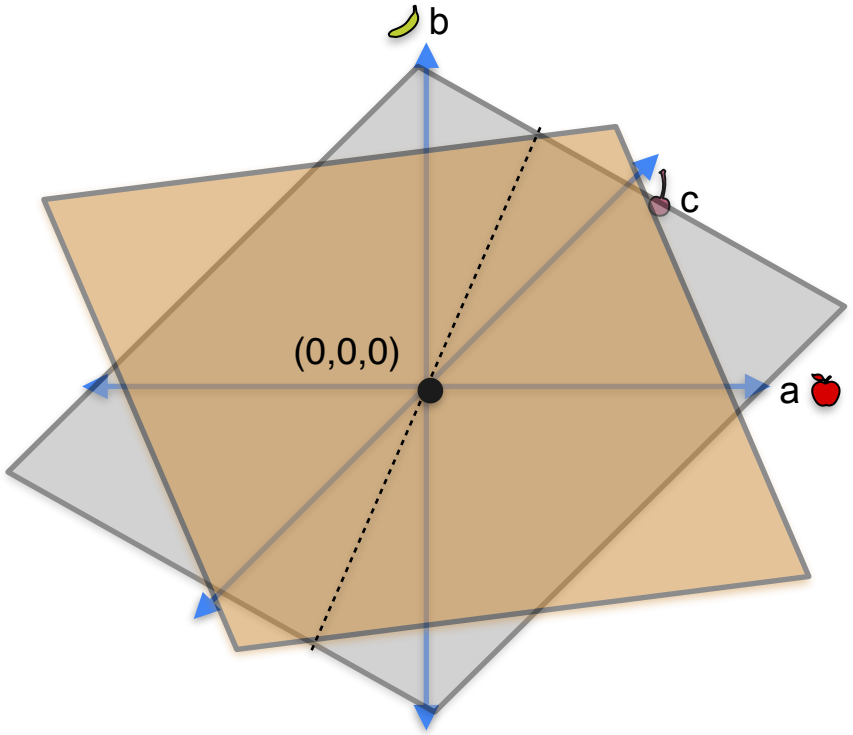

System 1

- $a + b + c = 0$
- $a + 2b + c = 0$
- $a + b + 2c = 0$

System 1

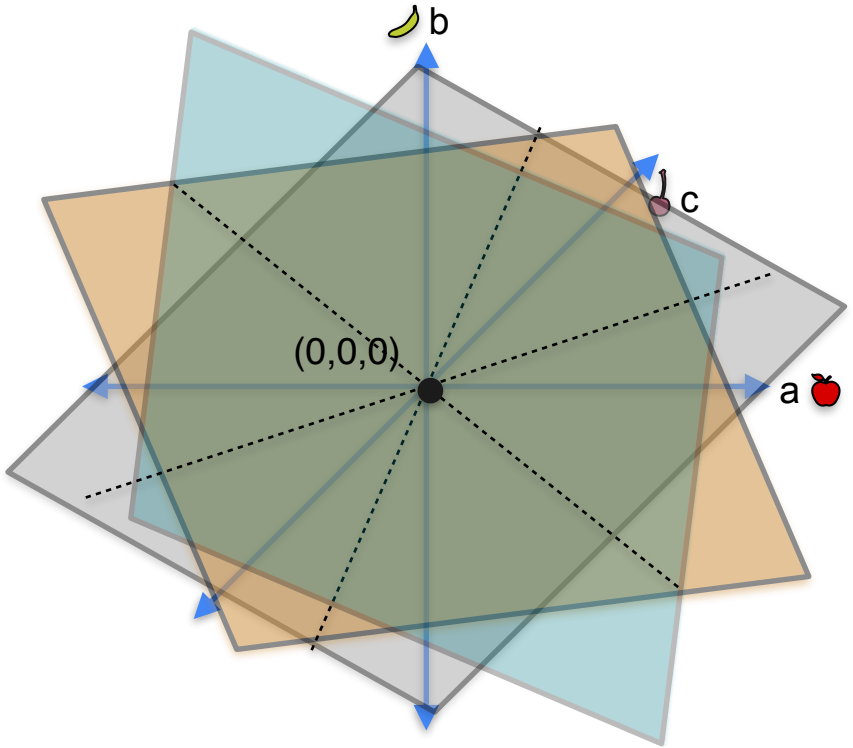

System 1

- $a + b + c = 0$
- $a + 2b + c = 0$
- $a + b + 2c = 0$

System 2

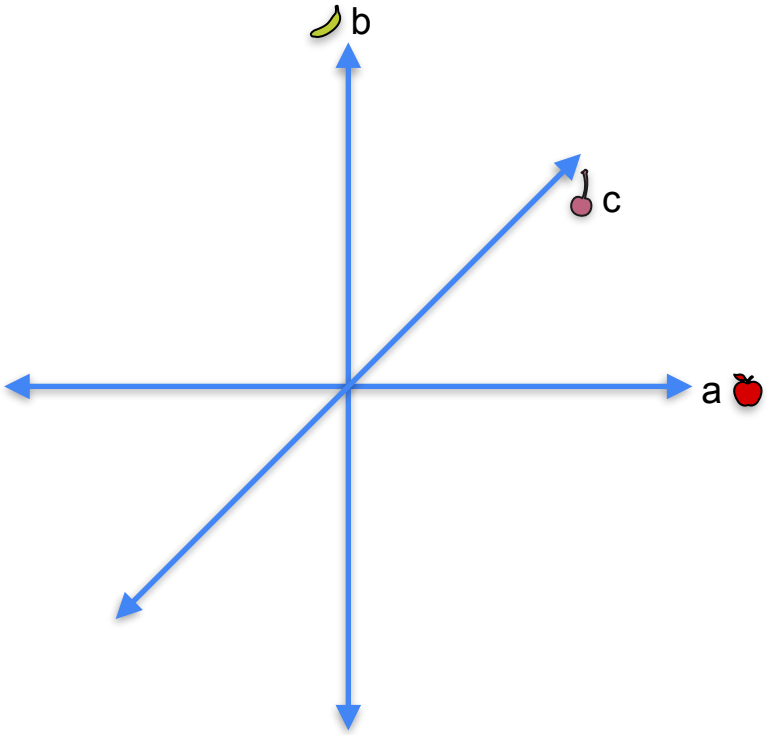

System 2

- $a + b + c = 0$
- $a + b + 2c = 0$
- $a + b + 3c = 0$

System 2

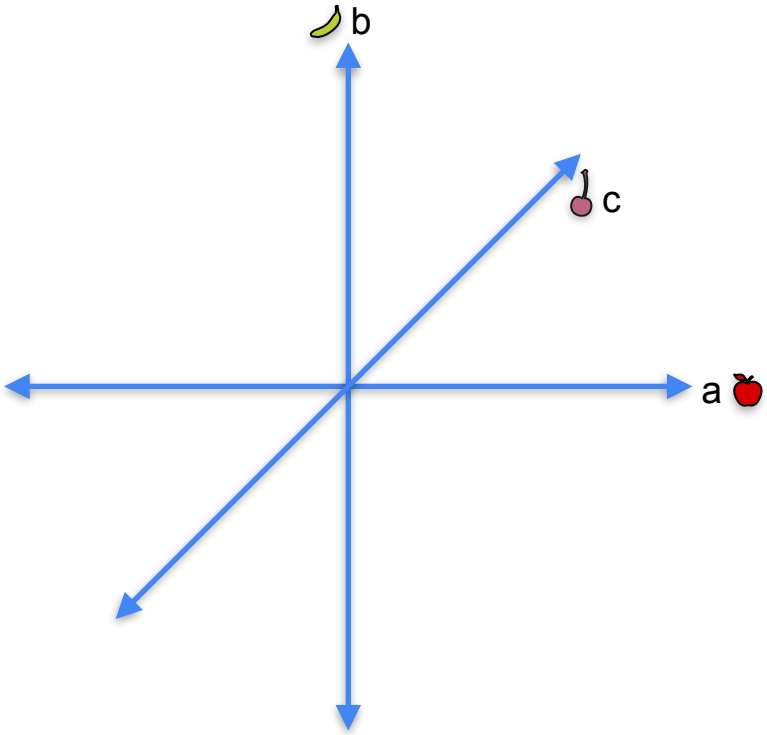

System 2

- $a + b + c = 0$
- $a + b + 2c = 0$
- $a + b + 3c = 0$

System 2

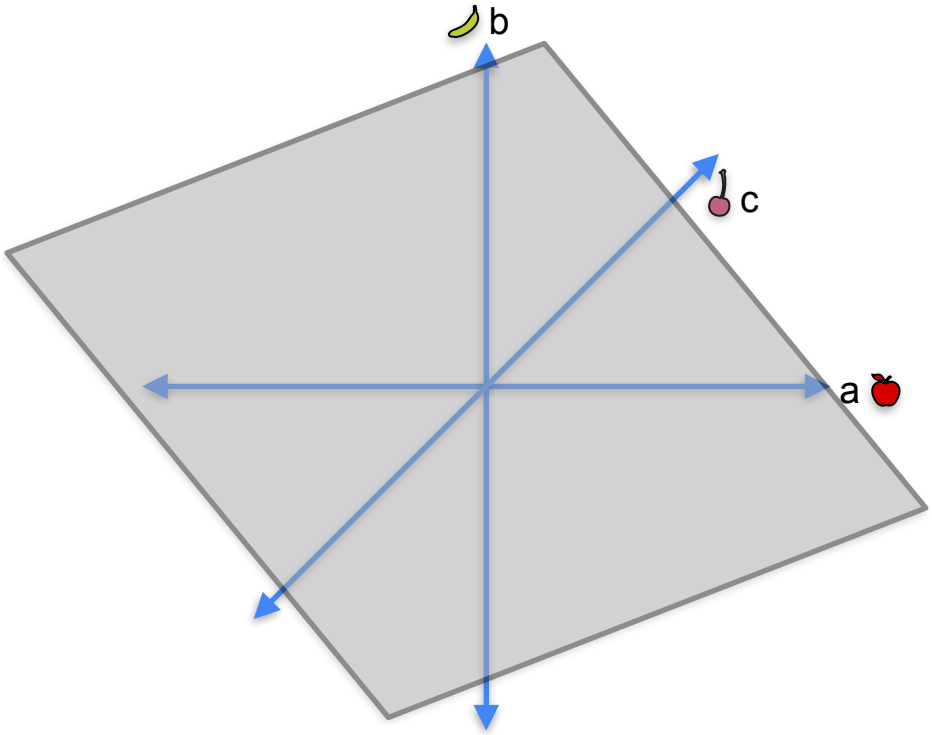

System 2

- $a + b + c = 0$
- $a + b + 2c = 0$
- $a + b + 3c = 0$

System 2

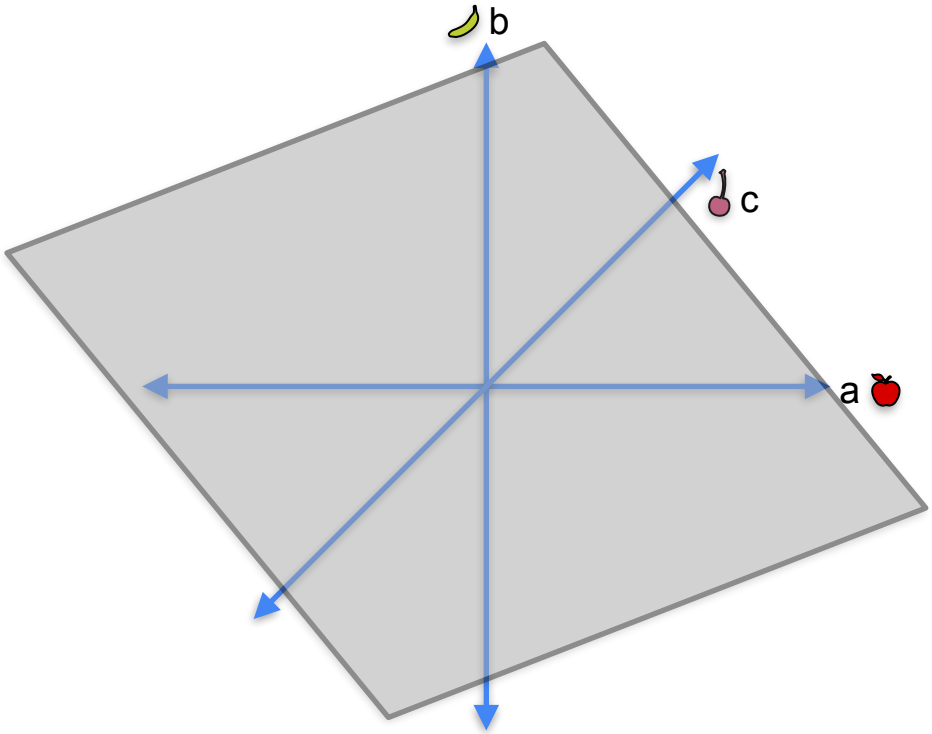

System 2

- $a + b + c = 0$
- $a + b + 2c = 0$
- $a + b + 3c = 0$

System 2

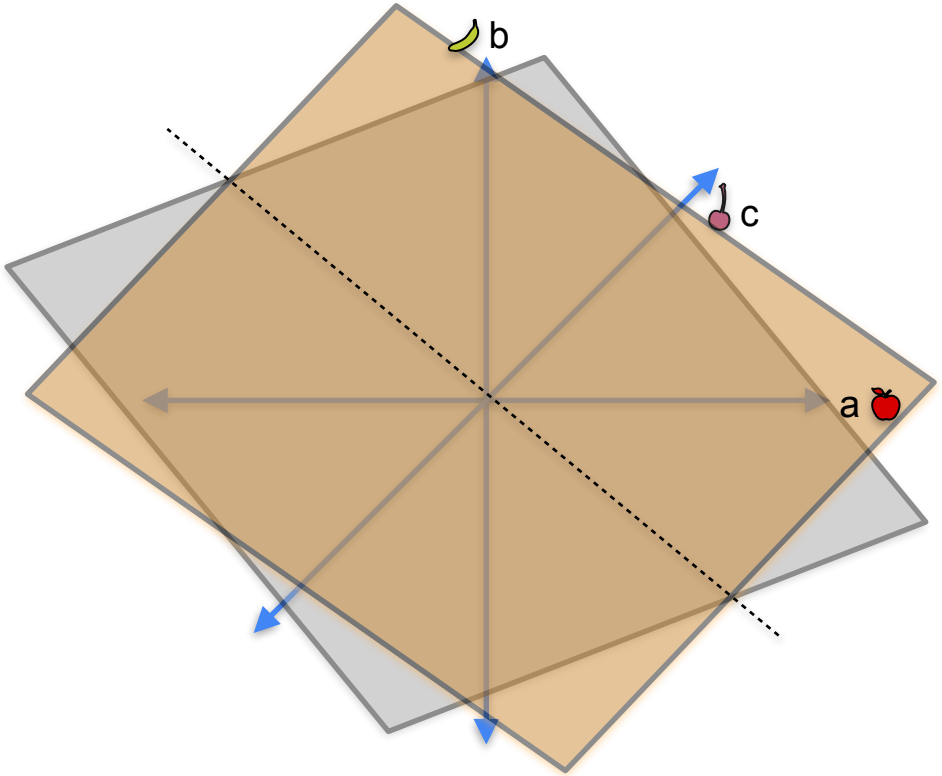

System 2

- $a + b + c = 0$
- $a + b + 2c = 0$
- $a + b + 3c = 0$

System 2

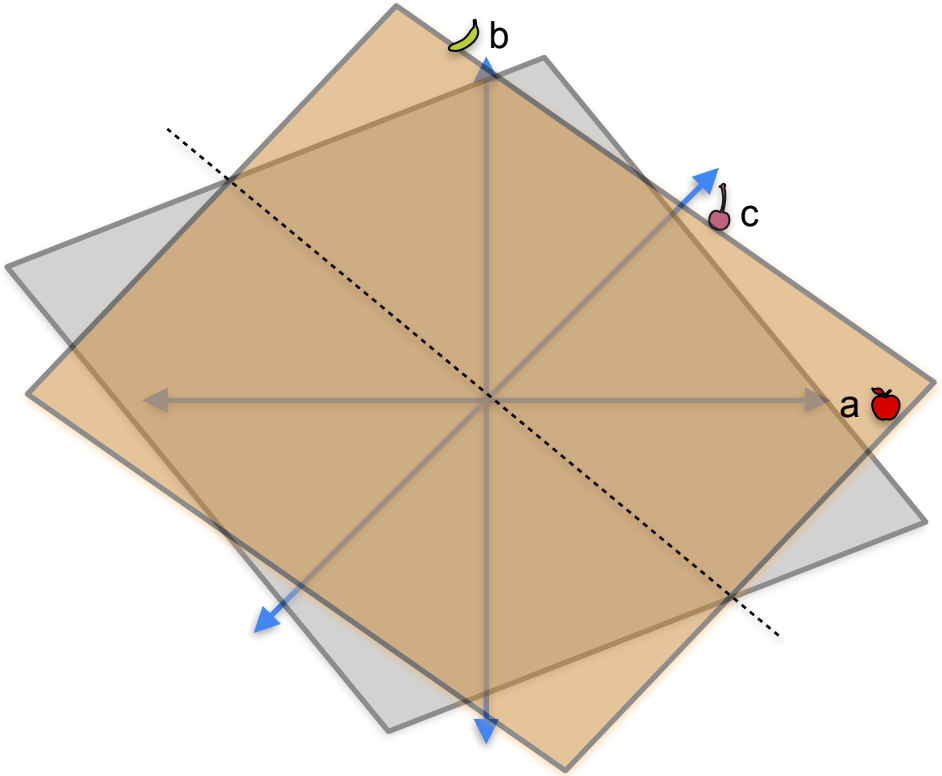

System 2

- $a + b + c = 0$
- $a + b + 2c = 0$
- $a + b + 3c = 0$

System 2

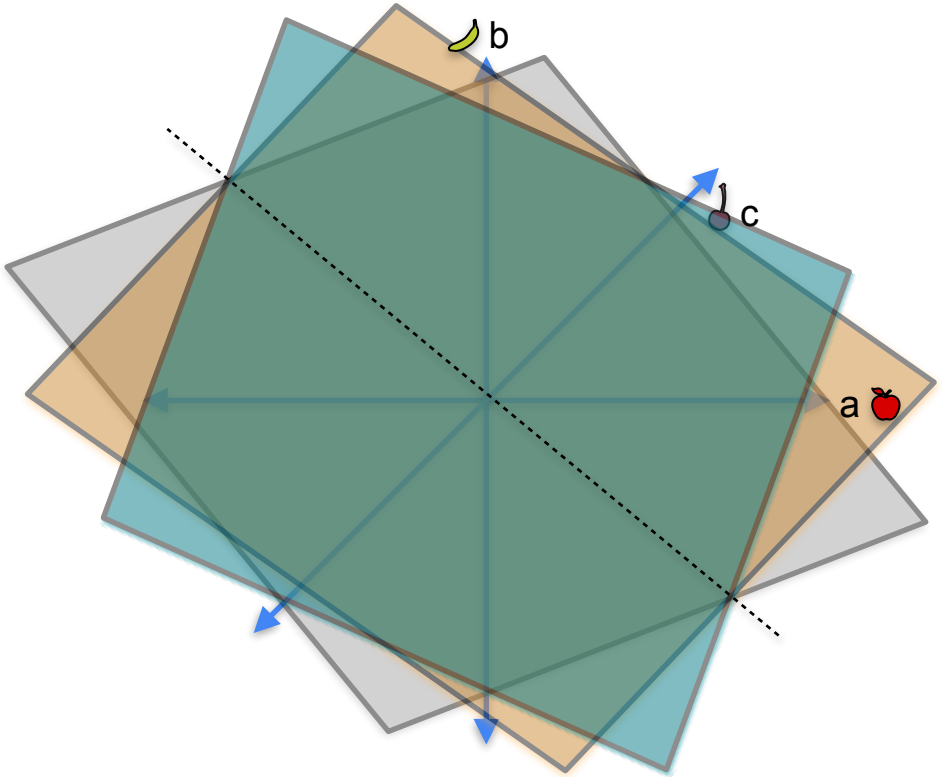

System 2

- $a + b + c = 0$
- $a + b + 2c = 0$
- $a + b + 3c = 0$

System 2

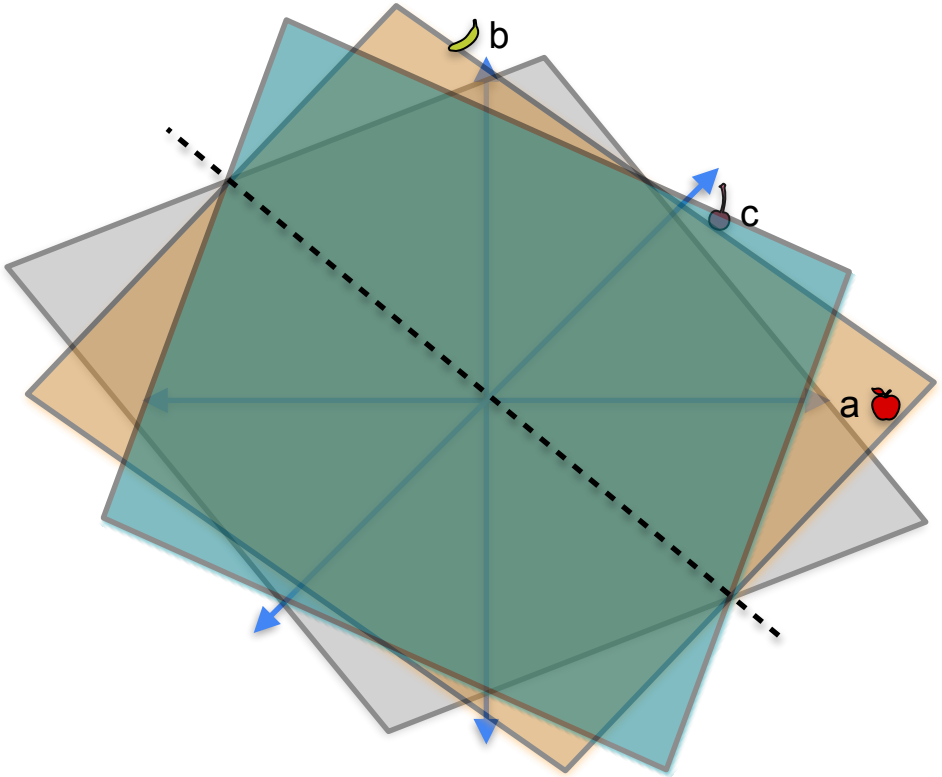

System 2

- $a + b + c = 0$
- $a + b + 2c = 0$
- $a + b + 3c = 0$

System 3

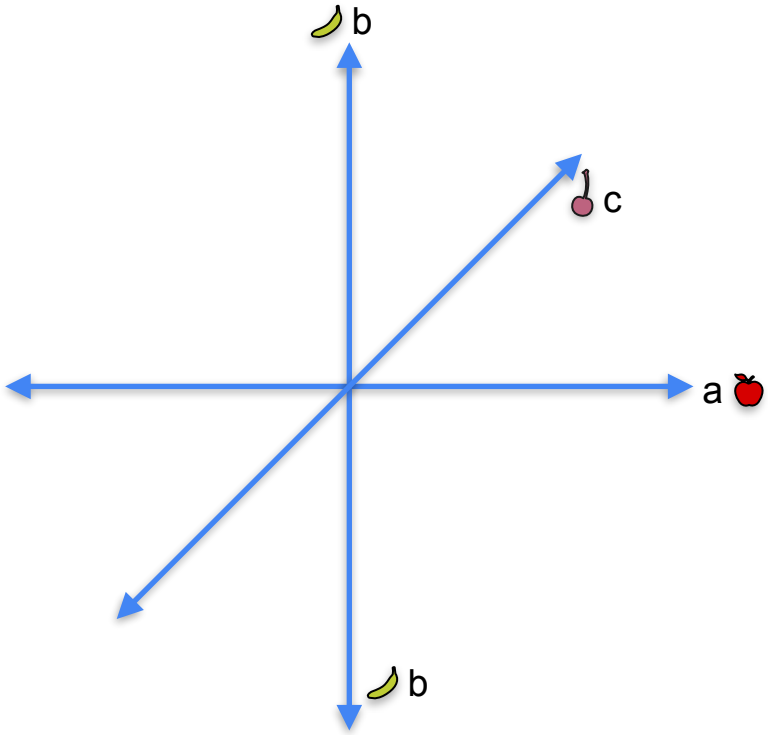

System 3

- $a + b + c = \mathbf{0}$
- $2a + 2b + 2c = \mathbf{0}$
- $3a + 3b + 3c = \mathbf{0}$

System 3

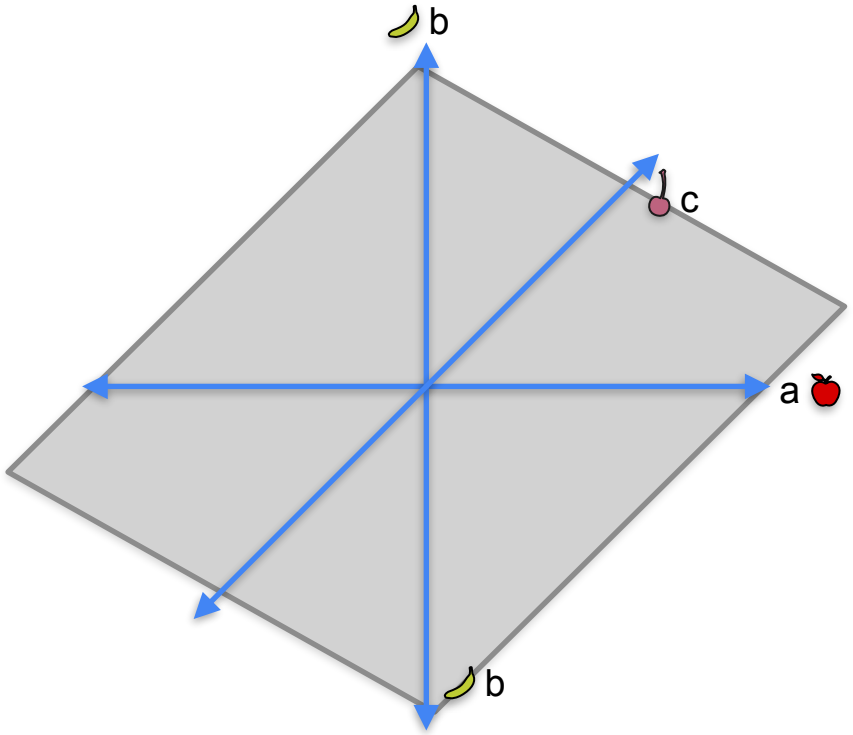

System 3

- $a + b + c = \mathbf{0}$
- $2a + 2b + 2c = \mathbf{0}$
- $3a + 3b + 3c = \mathbf{0}$

System 3

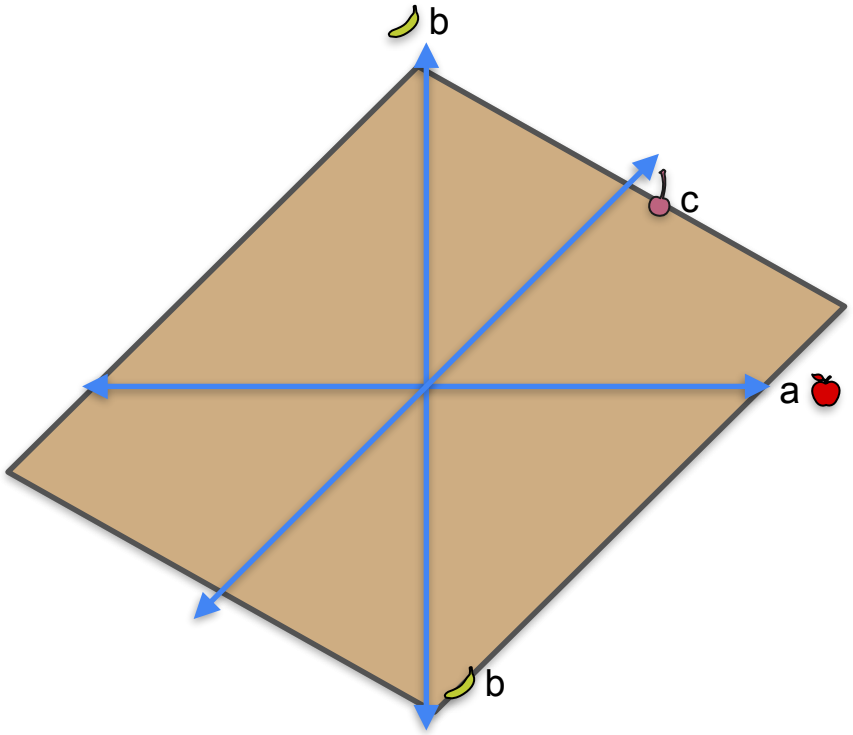

System 3

- $a + b + c = 0$
- $2a + 2b + 2c = 0$
- $3a + 3b + 3c = 0$

System 3

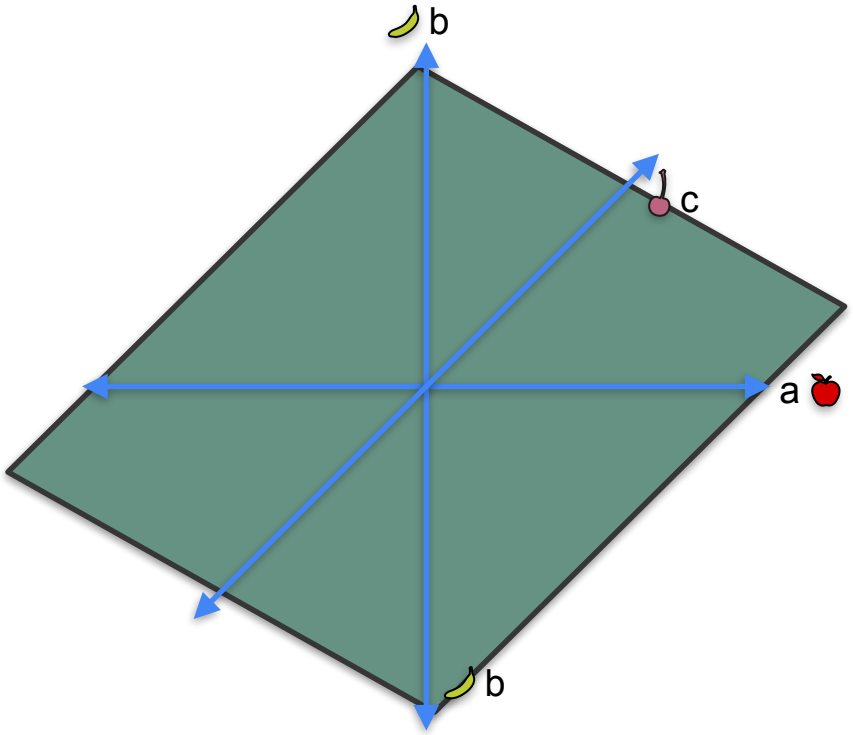

System 3

- $a + b + c = \mathbf{0}$
- $2a + 2b + 2c = \mathbf{0}$
- $3a + 3b + 3c = \mathbf{0}$

DeepLearning.AI

System of Linear Equations

Linear dependence and independence (3x3)

Linear dependence and independence

$a = 1$
$b = 2$
$a + b = 3$

Linear dependence and independence

$a = 1$
$b = 2$
$a + b = 3$

$a + 0b + 0c = 1$

Linear dependence and independence

$a = 1$
$b = 2$
$a + b = 3$

$a + 0b + 0c = 1$
$0a + b + 0c = 2$

Linear dependence and independence

$$a = 1$$
$$b = 2$$
$$a + b = 3$$

$$\begin{array}{rl} & a + 0b + 0c = 1 \\ + & 0a + b + 0c = 2 \\ \hline \end{array}$$

Linear dependence and independence

$$a = 1$$
$$b = 2$$
$$a + b = 3$$

$$\begin{array}{rl} & a + 0b + 0c = 1 \\ + & 0a + b + 0c = 2 \\ \hline & a + b + 0c = 3 \end{array}$$

Linear dependence and independence

$$a = 1$$
$$b = 2$$
$$a + b = 3$$

$$\begin{array}{rl} & a + 0b + 0c = 1 \\ + & 0a + b + 0c = 2 \\ \hline & a + b + 0c = 3 \end{array}$$

Linear dependence and independence

$a = 1$
$b = 2$
$a + b = 3$

$$
\begin{array}{rl}
 & a + 0b + 0c = 1 \\
+ & 0a + b + 0c = 2 \\
\hline
 & a + b + 0c = 3
\end{array}
$$

1	0	0
0	1	0
1	1	0

Linear dependence and independence

$a = 1$
$b = 2$
$a + b = 3$

$$
\begin{array}{rl}
 & a + 0b + 0c = 1 \\
+ & 0a + b + 0c = 2 \\
\hline
 & a + b + 0c = 3
\end{array}
$$

1	0	0
0	1	0
1	1	0

Row 1 + Row 2 = Row 3

Linear dependence and independence

$$a = 1$$
$$b = 2$$
$$a + b = 3$$

$$\begin{array}{rl} & a + 0b + 0c = 1 \\ + & 0a + b + 0c = 2 \\ \hline & a + b + 0c = 3 \end{array}$$

1	0	0
0	1	0
1	1	0

Row 1 + Row 2 = Row 3

Row 3 **depends** on rows 1 and 2

Linear dependence and independence

$a = 1$
$b = 2$
$a + b = 3$

$$
\begin{array}{rl}
 & a + 0b + 0c = 1 \\
+ & 0a + b + 0c = 2 \\
\hline
 & a + b + 0c = 3
\end{array}
$$

1	0	0
0	1	0
1	1	0

Row 1 + Row 2 = Row 3

Row 3 **depends** on rows 1 and 2

Rows are **linearly dependent**

Linear dependence and independence

$a = 1$
$b = 2$
$a + b = 3$

$$
\begin{array}{rl}
 & a + 0b + 0c = 1 \\
+ & 0a + b + 0c = 2 \\
\hline
 & a + b + 0c = 3
\end{array}
$$

1	0	0
0	1	0
1	1	0

Row 1 + Row 2 = Row 3

Row 3 **depends** on rows 1 and 2

Rows are **linearly dependent**

Linear dependence and independence

$a = 1$
$b = 2$
$a + b = 3$

$$
\begin{array}{rl}
 & a + 0b + 0c = 1 \\
+ & 0a + b + 0c = 2 \\
\hline
 & a + b + 0c = 3
\end{array}
$$

1	0	0
0	1	0
1	1	0

Row 1 + Row 2 = Row 3

Row 3 **depends** on rows 1 and 2

Rows are **linearly dependent**

Linear dependence and independence

$a = 1$
$b = 2$
$a + b = 3$

$$
\begin{array}{rl}
 & a + 0b + 0c = 1 \\
+ & 0a + b + 0c = 2 \\
\hline
 & a + b + 0c = 3
\end{array}
$$

1	0	0
0	1	0
1	1	0

Row 1 + Row 2 = Row 3

Row 3 **depends** on rows 1 and 2

Rows are **linearly dependent**

Linear dependence and independence

$a + b + c = \mathbf{0}$
$2a + 2b + 2c = \mathbf{0}$
$3a + 3b + 3c = \mathbf{0}$

1	1	1
2	2	2
3	3	3

Linear dependence and independence

$a + b + c = 0$

$2a + 2b + 2c = 0$

$3a + 3b + 3c = 0$

$a + b + c = 0$

1	1	1
2	2	2
3	3	3

Linear dependence and independence

$$a + b + c = 0$$
$$2a + 2b + 2c = 0$$
$$3a + 3b + 3c = 0$$

$$a + b + c = 0$$
$$2a + 2b + 2c = 0$$

1	1	1
2	2	2
3	3	3

Linear dependence and independence

$$a + b + c = 0$$
$$2a + 2b + 2c = 0$$
$$3a + 3b + 3c = 0$$

$$\begin{array}{rl} & a + b + c = 0 \\ + & 2a + 2b + 2c = 0 \\ \hline \end{array}$$

1	1	1
2	2	2
3	3	3

Linear dependence and independence

$$a + b + c = 0$$
$$2a + 2b + 2c = 0$$
$$3a + 3b + 3c = 0$$

$$\begin{array}{rl} & a + b + c = 0 \\ + & 2a + 2b + 2c = 0 \\ \hline & 3a + 3b + 3c = 0 \end{array}$$

1	1	1
2	2	2
3	3	3

Linear dependence and independence

$$a + b + c = 0$$
$$2a + 2b + 2c = 0$$
$$3a + 3b + 3c = 0$$

$$\begin{array}{rl} & a + b + c = 0 \\ + & 2a + 2b + 2c = 0 \\ \hline & 3a + 3b + 3c = 0 \end{array}$$

1	1	1
2	2	2
3	3	3

Linear dependence and independence

$$a + b + c = 0$$
$$2a + 2b + 2c = 0$$
$$3a + 3b + 3c = 0$$

$$\begin{array}{rl} & a + b + c = 0 \\ + & 2a + 2b + 2c = 0 \\ \hline & 3a + 3b + 3c = 0 \end{array}$$

1	1	1
2	2	2
3	3	3

Row 1 + Row 2 = Row 3

Linear dependence and independence

$$a + b + c = 0$$
$$2a + 2b + 2c = 0$$
$$3a + 3b + 3c = 0$$

$$\begin{array}{rl} & a + b + c = 0 \\ + & 2a + 2b + 2c = 0 \\ \hline & 3a + 3b + 3c = 0 \end{array}$$

1	1	1
2	2	2
3	3	3

Row 1 + Row 2 = Row 3

Row 3 **depends** on rows 1 and 2

Linear dependence and independence

$$a + b + c = 0$$
$$2a + 2b + 2c = 0$$
$$3a + 3b + 3c = 0$$

$$\begin{array}{rl} & a + b + c = 0 \\ + & 2a + 2b + 2c = 0 \\ \hline & 3a + 3b + 3c = 0 \end{array}$$

1	1	1
2	2	2
3	3	3

Row 1 + Row 2 = Row 3

Row 3 **depends** on rows 1 and 2

Rows are **linearly dependent**

Linear dependence and independence

$$a + b + c = 0$$
$$a + b + 2c = 0$$
$$a + b + 3c = 0$$

1	1	1
1	1	2
1	1	3

Linear dependence and independence

$$a + b + c = 0$$
$$a + b + 2c = 0$$
$$a + b + 3c = 0$$

$$a + b + c = 0$$

1	1	1
1	1	2
1	1	3

Linear dependence and independence

$$a + b + c = 0$$
$$a + b + 2c = 0$$
$$a + b + 3c = 0$$

$$a + b + c = 0$$
$$a + b + 3c = 0$$

1	1	1
1	1	2
1	1	3

Linear dependence and independence

$$a + b + c = 0$$
$$a + b + 2c = 0$$
$$a + b + 3c = 0$$

$$\begin{array}{rl} & a + b + c = 0 \\ + & a + b + 3c = 0 \\ \hline \end{array}$$

1	1	1
1	1	2
1	1	3

Linear dependence and independence

$$a + b + c = 0$$
$$a + b + 2c = 0$$
$$a + b + 3c = 0$$

$$\begin{array}{rl} & a + b + c = 0 \\ + & a + b + 3c = 0 \\ \hline & 2a + 2b + 4c = 0 \end{array}$$

1	1	1
1	1	2
1	1	3

Linear dependence and independence

$$a + b + c = 0$$
$$a + b + 2c = 0$$
$$a + b + 3c = 0$$

$$\begin{array}{rl} & a + b + c = 0 \\ + & a + b + 3c = 0 \\ \hline & 2a + 2b + 4c = 0 \end{array}$$

$$\downarrow \div 2$$

1	1	1
1	1	2
1	1	3

Linear dependence and independence

$$a + b + c = 0$$
$$a + b + 2c = 0$$
$$a + b + 3c = 0$$

$$\begin{array}{rl} & a + b + c = 0 \\ + & a + b + 3c = 0 \\ \hline & 2a + 2b + 4c = 0 \end{array}$$

$$\downarrow \div 2$$

$$a + b + 2c = 0$$

1	1	1
1	1	2
1	1	3

Linear dependence and independence

$$a + b + c = 0$$
$$a + b + 2c = 0$$
$$a + b + 3c = 0$$

$$\begin{array}{rl} & a + b + c = 0 \\ + & a + b + 3c = 0 \\ \hline & 2a + 2b + 4c = 0 \end{array}$$

$$\div 2$$

$$a + b + 2c = 0$$

1	1	1
1	1	2
1	1	3

Linear dependence and independence

$$a + b + c = 0$$
$$a + b + 2c = 0$$
$$a + b + 3c = 0$$

$$\begin{array}{rl} & a + b + c = 0 \\ + & a + b + 3c = 0 \\ \hline & 2a + 2b + 4c = 0 \end{array}$$

$$\div 2$$

$$a + b + 2c = 0$$

1	1	1
1	1	2
1	1	3

Average of Row 1 and Row 3 is Row 2
Row 2 **depends** on rows 1 and 3

Linear dependence and independence

$$a + b + c = 0$$
$$a + b + 2c = 0$$
$$a + b + 3c = 0$$

$$\begin{array}{rl} & a + b + c = 0 \\ + & a + b + 3c = 0 \\ \hline & 2a + 2b + 4c = 0 \end{array}$$

$$\div 2$$

$$a + b + 2c = 0$$

1	1	1
1	1	2
1	1	3

Average of Row 1 and Row 3 is Row 2

Row 2 **depends** on rows 1 and 3

Rows are **linearly dependent**

Linear dependence and independence

$$a + b + c = 0$$
$$a + 2b + c = 0$$
$$a + b + 2c = 0$$

1	1	1
1	2	1
1	1	2

Linear dependence and independence

$a + b + c = 0$

$a + 2b + c = 0$ → No relations between equations

$a + b + 2c = 0$

1	1	1
1	2	1
1	1	2

Linear dependence and independence

$a + b + c = 0$
$a + 2b + c = 0$ → No relations between equations
$a + b + 2c = 0$

1	1	1
1	2	1
1	1	2

No relations between rows

Linear dependence and independence

$a + b + c = 0$
$a + 2b + c = 0$ → No relations between equations
$a + b + 2c = 0$

1	1	1
1	2	1
1	1	2

No relations between rows

Rows are **linearly independent**

Quiz: Linear dependence and independence

Problem: Determine if the following matrices have linearly dependent or independent rows

1	0	1
0	1	0
3	2	3

1	1	1
1	1	2
0	0	-1

1	1	1
0	2	2
0	0	3

1	2	5
0	3	-2
2	4	10

Solution: Linear dependence and independence

Problem: Determine if the following matrices have linear dependent or independent rows

1	0	1
0	1	0
3	2	3

1	1	1
1	1	2
0	0	-1

1	1	1
0	2	2
0	0	3

1	2	5
0	3	-2
2	4	10

Solution: Linear dependence and independence

Problem: Determine if the following matrices have linear dependent or independent rows

1	0	1
0	1	0
3	2	3

1	1	1
1	1	2
0	0	-1

1	1	1
0	2	2
0	0	3

1	2	5
0	3	-2
2	4	10

3Row1 + 2Row2 = Row3

Dependent (singular)

Solution: Linear dependence and independence

Problem: Determine if the following matrices have linear dependent or independent rows

1	0	1
0	1	0
3	2	3

3Row1 + 2Row2 = Row3

Dependent (singular)

1	1	1
1	1	2
0	0	-1

Row1 - Row2 = Row3

Dependent (singular)

1	1	1
0	2	2
0	0	3

1	2	5
0	3	-2
2	4	10

Solution: Linear dependence and independence

Problem: Determine if the following matrices have linear dependent or independent rows

1	0	1
0	1	0
3	2	3

3Row1 + 2Row2 = Row3

Dependent (singular)

1	1	1
1	1	2
0	0	-1

Row1 - Row2 = Row3

Dependent (singular)

1	1	1
0	2	2
0	0	3

No relations

Independent (Non-singular)

1	2	5
0	3	-2
2	4	10

Solution: Linear dependence and independence

Problem: Determine if the following matrices have linear dependent or independent rows

1	0	1
0	1	0
3	2	3

3Row1 + 2Row2 = Row3

Dependent (singular)

1	1	1
1	1	2
0	0	-1

Row1 - Row2 = Row3

Dependent (singular)

1	1	1
0	2	2
0	0	3

No relations

Independent (Non-singular)

1	2	5
0	3	-2
2	4	10

2Row1 = Row3

Dependent (singular)

DeepLearning.AI

System of Linear Equations

The determinant (3x3)

Diagonals in a 3x3 matrix

Diagonals in a 3x3 matrix

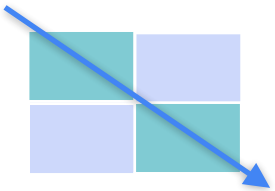

Diagonals in a 3x3 matrix

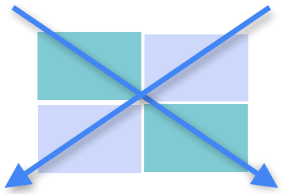

Diagonals in a 3x3 matrix

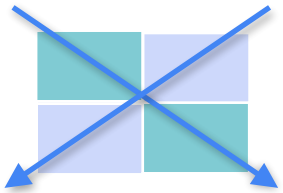

Diagonals in a 3x3 matrix

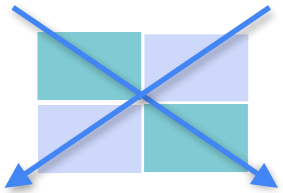

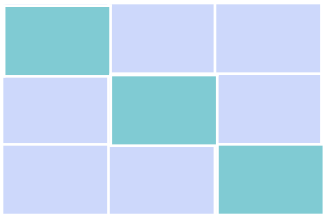

Diagonals in a 3x3 matrix

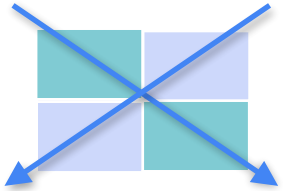

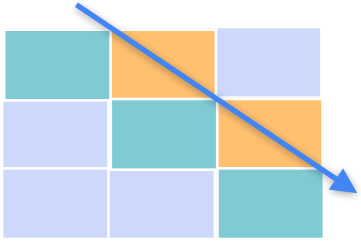

Diagonals in a 3x3 matrix

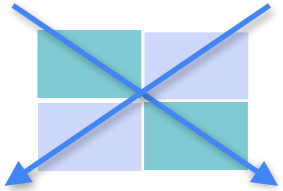

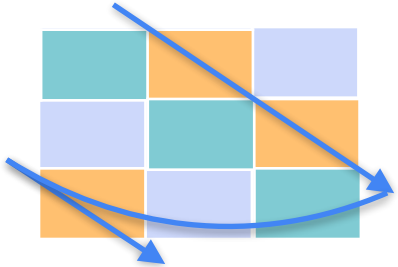

Diagonals in a 3x3 matrix

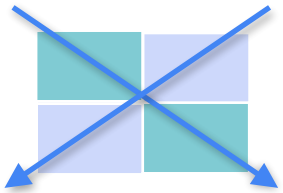

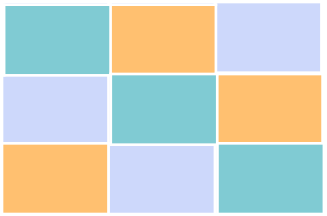

Diagonals in a 3x3 matrix

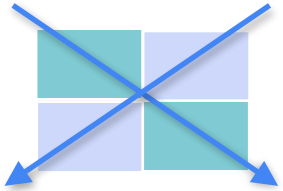

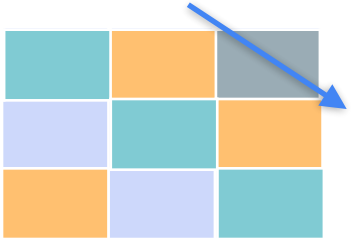

Diagonals in a 3x3 matrix

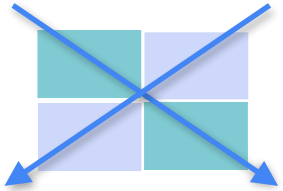

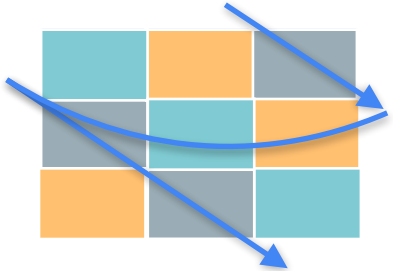

Diagonals in a 3x3 matrix

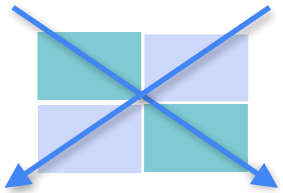

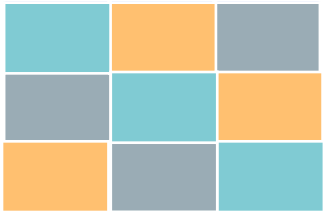

Determinant

Determinant

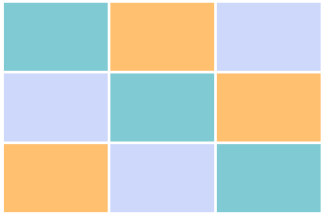

Add

Determinant

Add

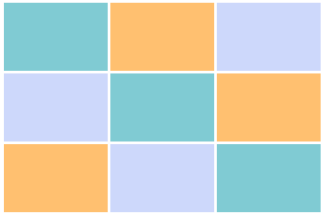

Subtract

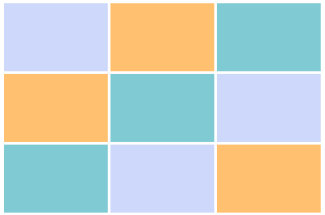

The determinant

1	1	1
1	2	1
1	1	2

The determinant

1	1	1
1	2	1
1	1	2

The determinant

1	1	1
1	2	1
1	1	2

1		
	2	
		2

$$+ \quad 1 \cdot 2 \cdot 2$$

The determinant

1	1	1
1	2	1
1	1	2

1		
	2	
		2

$$+ \quad 1 \cdot 2 \cdot 2$$

The determinant

1	1	1
1	2	1
1	1	2

1		
	2	
		2

$$+ \; 1 \cdot 2 \cdot 2$$

		1
	1	
1		

$$+ \; 1 \cdot 1 \cdot 1$$

The determinant

1	1	1
1	2	1
1	1	2

1		
	2	
		2

$$+ \; 1 \cdot 2 \cdot 2$$

		1
		1
1		

$$+ \; 1 \cdot 1 \cdot 1$$

The determinant

1	1	1
1	2	1
1	1	2

1		
	2	
		2

$+ \; 1 \cdot 2 \cdot 2$

	1	
		1
1		

$+ \; 1 \cdot 1 \cdot 1$

		1
1		
	1	

$+ \; 1 \cdot 1 \cdot 1$

The determinant

1	1	1
1	2	1
1	1	2

1		
	2	
		2

$$+ \; 1 \cdot 2 \cdot 2$$

	1	
		1
1		

$$+ \; 1 \cdot 1 \cdot 1$$

		1
1		
	1	

$$+ \; 1 \cdot 1 \cdot 1$$

The determinant

1	1	1
1	2	1
1	1	2

1		
	2	
		2

$$+ \; 1 \cdot 2 \cdot 2$$

	1	
		1
1		

$$+ \; 1 \cdot 1 \cdot 1$$

		1
1		
	1	

$$+ \; 1 \cdot 1 \cdot 1$$

		1
	2	
1		

$$- \; 1 \cdot 2 \cdot 1$$

The determinant

1	1	1
1	2	1
1	1	2

1		
	2	
		2

$$+ \; 1 \cdot 2 \cdot 2$$

	1	
		1
1		

$$+ \; 1 \cdot 1 \cdot 1$$

		1
1		
	1	

$$+ \; 1 \cdot 1 \cdot 1$$

		1
	2	
1		

$$- \; 1 \cdot 2 \cdot 1$$

The determinant

1	1	1
1	2	1
1	1	2

1		
	2	
		2

$$+ \; 1 \cdot 2 \cdot 2$$

	1	
		1
1		

$$+ \; 1 \cdot 1 \cdot 1$$

		1
1		
	1	

$$+ \; 1 \cdot 1 \cdot 1$$

		1
	2	
1		

$$- \; 1 \cdot 2 \cdot 1$$

1		
		1
	1	

$$- \; 1 \cdot 1 \cdot 1$$

The determinant

1	1	1
1	2	1
1	1	2

1		
	2	
		2

$$+ \; 1 \cdot 2 \cdot 2$$

	1	
		1
1		

$$+ \; 1 \cdot 1 \cdot 1$$

		1
1		
	1	

$$+ \; 1 \cdot 1 \cdot 1$$

		1
	2	
1		

$$- \; 1 \cdot 2 \cdot 1$$

1		
		1
	1	

$$- \; 1 \cdot 1 \cdot 1$$

The determinant

1	1	1
1	2	1
1	1	2

1		
	2	
		2

$$+\ 1 \cdot 2 \cdot 2$$

	1	
		1
1		

$$+\ 1 \cdot 1 \cdot 1$$

		1
1		
	1	

$$+\ 1 \cdot 1 \cdot 1$$

		1
	2	
1		

$$-\ 1 \cdot 2 \cdot 1$$

1		
		1
	1	

$$-\ 1 \cdot 1 \cdot 1$$

	1	
1		
		2

$$-\ 1 \cdot 1 \cdot 2$$

The determinant

1	1	1
1	2	1
1	1	2

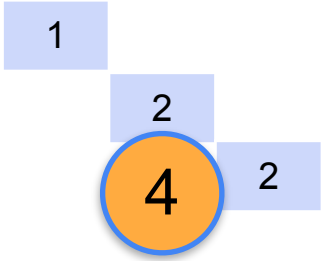

$$+\ 1 \cdot 2 \cdot 2$$

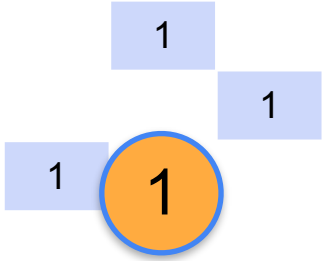

$$+\ 1 \cdot 1 \cdot 1$$

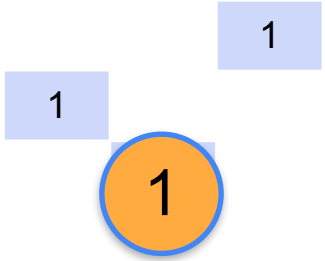

$$+\ 1 \cdot 1 \cdot 1$$

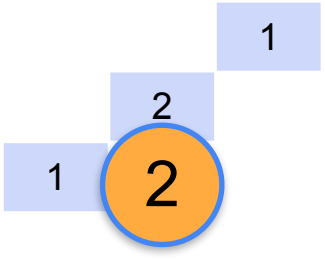

$$-\ 1 \cdot 2 \cdot 1$$

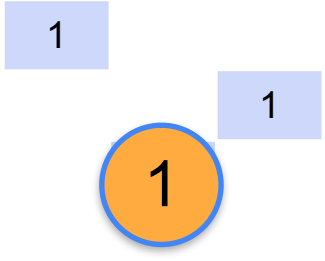

$$-\ 1 \cdot 1 \cdot 1$$

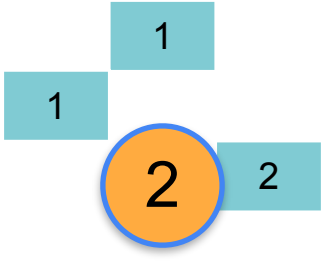

$$-\ 1 \cdot 1 \cdot 2$$

The determinant

1	1	1
1	2	1
1	1	2

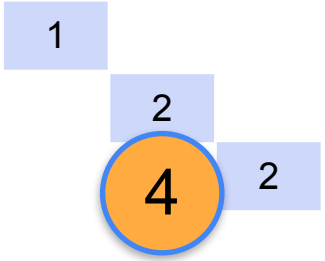

$+ \; 1 \cdot 2 \cdot 2$

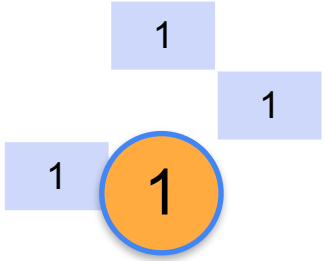

$+ \; 1 \cdot 1 \cdot 1$

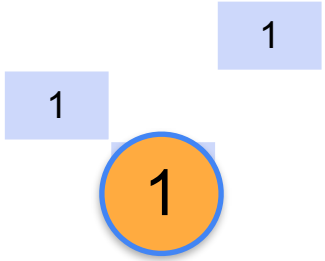

$+ \; 1 \cdot 1 \cdot 1$

Det = 4+1+1
-2-1-2

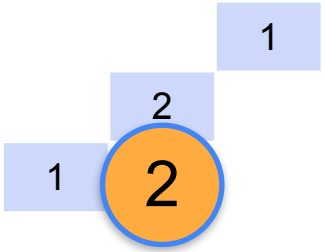

$- \; 1 \cdot 2 \cdot 1$

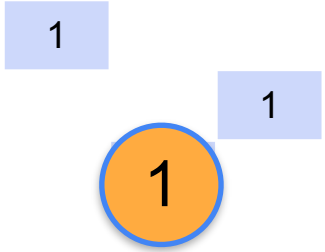

$- \; 1 \cdot 1 \cdot 1$

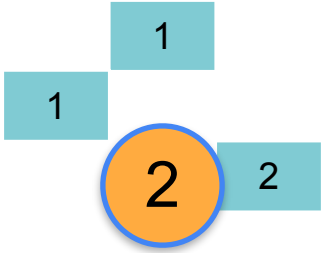

$- \; 1 \cdot 1 \cdot 2$

The determinant

1	1	1
1	2	1
1	1	2

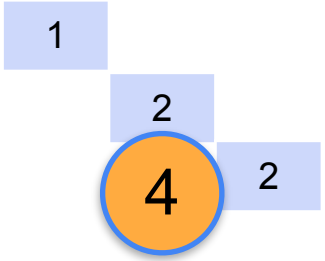

$+ \; 1 \cdot 2 \cdot 2$

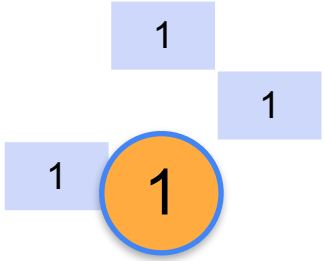

$+ \; 1 \cdot 1 \cdot 1$

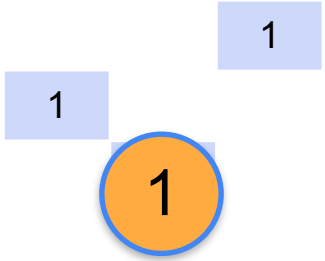

$+ \; 1 \cdot 1 \cdot 1$

Det = 4+1+1
-2-1-2

= 1

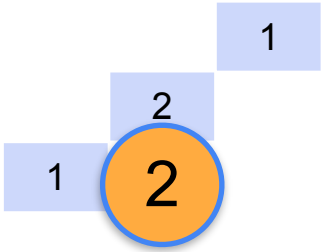

$- \; 1 \cdot 2 \cdot 1$

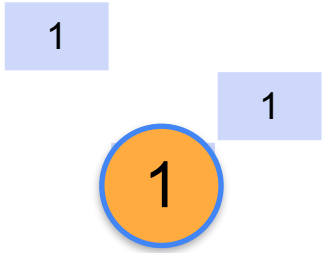

$- \; 1 \cdot 1 \cdot 1$

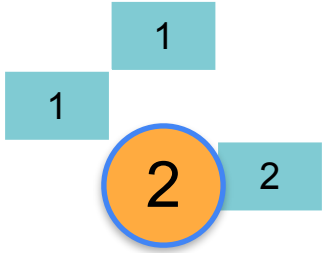

$- \; 1 \cdot 1 \cdot 2$

Quiz: Determinants

Problem: Find the determinant of the following matrices (from the previous quiz). Verify that those with determinant 0 are precisely the singular matrices.

1	0	1
0	1	0
3	3	3

1	1	1
1	1	2
0	0	-1

1	1	1
0	2	2
0	0	3

1	2	5
0	3	-2
2	4	10

Solution: Determinants

Problem: Find the determinant of the following matrices (from the previous quiz). Verify that those with determinant 0 are precisely the singular matrices.

1	0	1
0	1	0
3	3	3

1	1	1
1	1	2
0	0	-1

1	1	1
0	2	2
0	0	3

1	2	5
0	3	-2
2	4	10

Solution: Determinants

Problem: Find the determinant of the following matrices (from the previous quiz). Verify that those with determinant 0 are precisely the singular matrices.

1	0	1
0	1	0
3	3	3

1	1	1
1	1	2
0	0	-1

1	1	1
0	2	2
0	0	3

1	2	5
0	3	-2
2	4	10

Determinant = 0

Singular

Solution: Determinants

Problem: Find the determinant of the following matrices (from the previous quiz). Verify that those with determinant 0 are precisely the singular matrices.

1	0	1
0	1	0
3	3	3

Determinant = 0

Singular

1	1	1
1	1	2
0	0	-1

Determinant = 0

Singular

1	1	1
0	2	2
0	0	3

1	2	5
0	3	-2
2	4	10

Solution: Determinants

Problem: Find the determinant of the following matrices (from the previous quiz). Verify that those with determinant 0 are precisely the singular matrices.

1	0	1
0	1	0
3	3	3

Determinant = 0

Singular

1	1	1
1	1	2
0	0	-1

Determinant = 0

Singular

1	1	1
0	2	2
0	0	3

Determinant = 6

Non-singular

1	2	5
0	3	-2
2	4	10

Solution: Determinants

Problem: Find the determinant of the following matrices (from the previous quiz). Verify that those with determinant 0 are precisely the singular matrices.

1	0	1
0	1	0
3	3	3

Determinant = 0

Singular

1	1	1
1	1	2
0	0	-1

Determinant = 0

Singular

1	1	1
0	2	2
0	0	3

Determinant = 6

Non-singular

1	2	5
0	3	-2
2	4	10

Determinant = 0

Singular

The determinant

1	1	1
0	2	2
0	0	3

Det = 6+0+0-0-0-0

= 6

The determinant

1	1	1
0	2	2
0	0	3

1		
	2	
		3

$$+ \quad 1 \cdot 2 \cdot 3$$

Det = 6+0+0-0-0-0

= 6

The determinant

1	1	1
0	2	2
0	0	3

1		
	2	
		3

$$+ \; 1 \cdot 2 \cdot 3$$

	1	
		2
0		

$$+ \; 1 \cdot 2 \cdot 0$$

Det = 6+0+0-0-0-0

= 6

The determinant

1	1	1
0	2	2
0	0	3

1		
	2	
		3

$+ \; 1 \cdot 2 \cdot 3$

	1	
		2
0		

$+ \; 1 \cdot 2 \cdot 0$

		1
0		
	0	

$+ \; 1 \cdot 0 \cdot 0$

Det = 6+0+0-0-0-0

= 6

The determinant

1	1	1
0	2	2
0	0	3

1		
	2	
		3

$$+\ 1 \cdot 2 \cdot 3$$

	1	
		2
0		

$$+\ 1 \cdot 2 \cdot 0$$

		1
0		
	0	

$$+\ 1 \cdot 0 \cdot 0$$

Det = 6+0+0-0-0-0

= 6

		1
	2	
0		

$$-\ 1 \cdot 2 \cdot 0$$

The determinant

1	1	1
0	2	2
0	0	3

1		
	2	
		3

$$+\ 1 \cdot 2 \cdot 3$$

	1	
		2
0		

$$+\ 1 \cdot 2 \cdot 0$$

		1
0		
	0	

$$+\ 1 \cdot 0 \cdot 0$$

Det = 6+0+0-0-0-0

= 6

		1
	2	
0		

$$-\ 1 \cdot 2 \cdot 0$$

1		
		2
	0	

$$-\ 1 \cdot 2 \cdot 0$$

The determinant

1	1	1
0	2	2
0	0	3

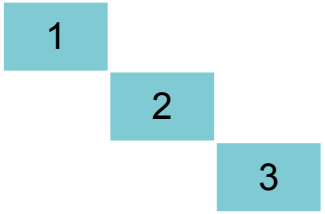

$$+\ 1 \cdot 2 \cdot 3$$

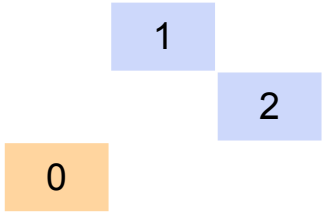

$$+\ 1 \cdot 2 \cdot 0$$

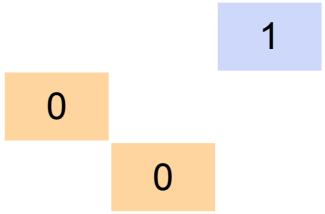

$$+\ 1 \cdot 0 \cdot 0$$

Det = 6+0+0-0-0-0

= 6

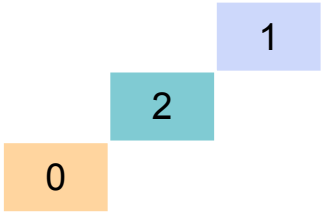

$$-\ 1 \cdot 2 \cdot 0$$

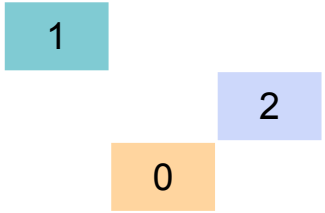

$$-\ 1 \cdot 2 \cdot 0$$

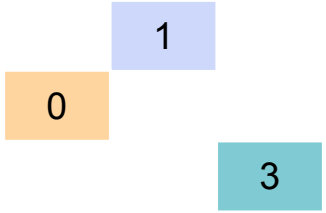

$$-\ 1 \cdot 0 \cdot 3$$

The determinant

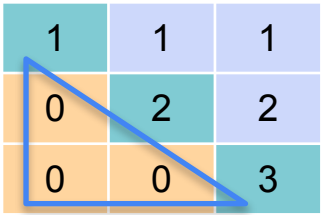

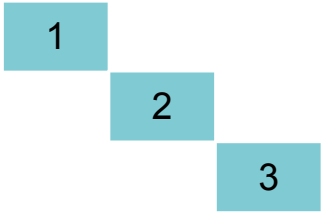

$$+\ 1 \cdot 2 \cdot 3$$

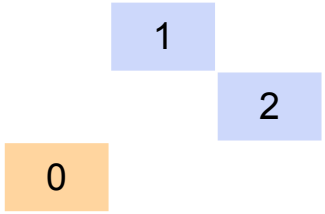

$$+\ 1 \cdot 2 \cdot 0$$

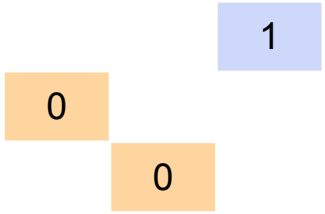

$$+\ 1 \cdot 0 \cdot 0$$

Det = 6+0+0-0-0-0

= 6

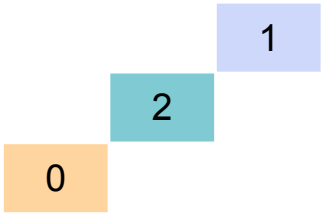

$$-\ 1 \cdot 2 \cdot 0$$

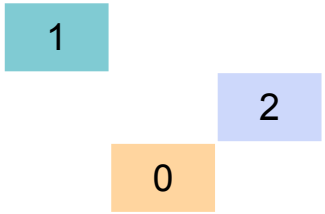

$$-\ 1 \cdot 2 \cdot 0$$

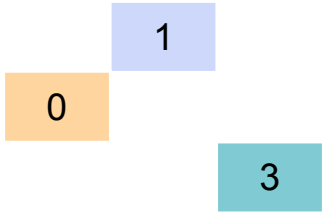

$$-\ 1 \cdot 0 \cdot 3$$

The determinant

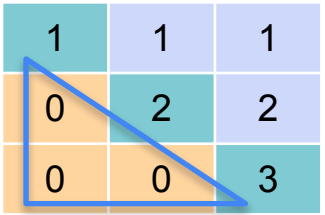

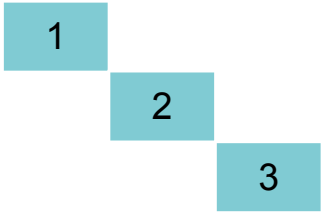

$+ \; 1 \cdot 2 \cdot 3$

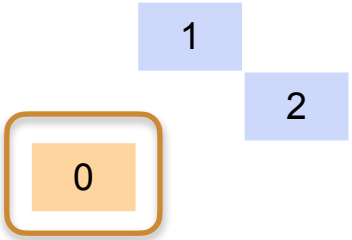

$+ \; 1 \cdot 2 \cdot 0$

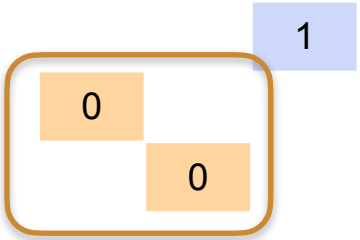

$+ \; 1 \cdot 0 \cdot 0$

Det = 6+0+0-0-0-0

= 6

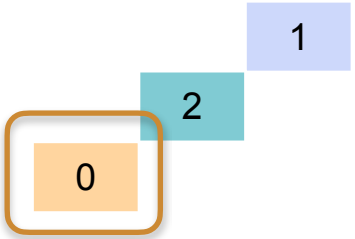

$- \; 1 \cdot 2 \cdot 0$

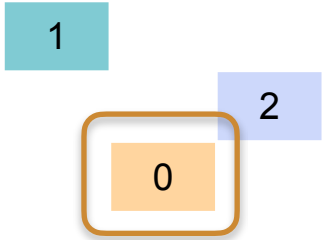

$- \; 1 \cdot 2 \cdot 0$

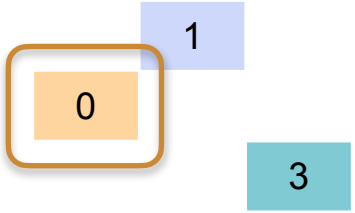

$- \; 1 \cdot 0 \cdot 3$

The determinant

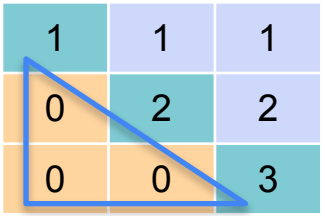

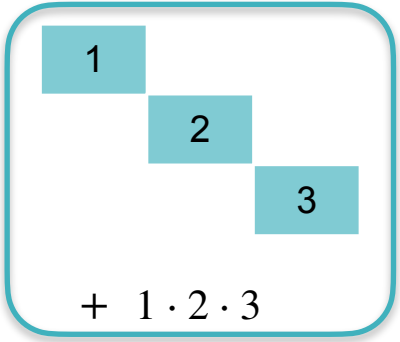

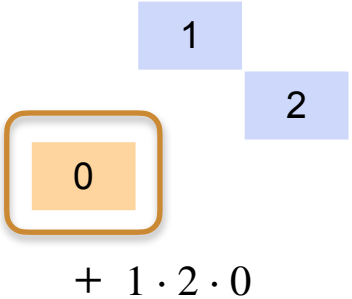

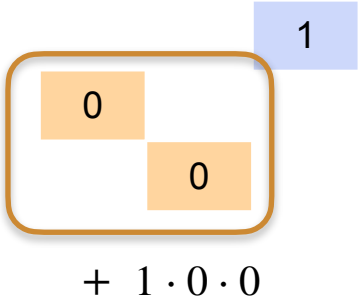

Det = 6+0+0-0-0-0

= 6

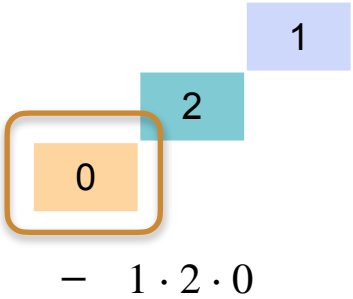

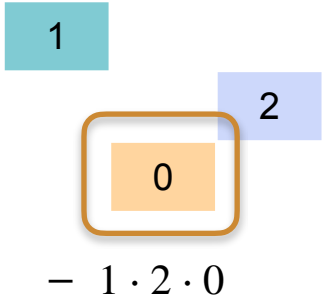

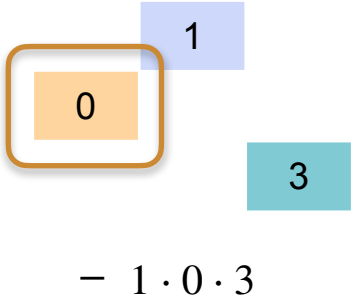

The determinant

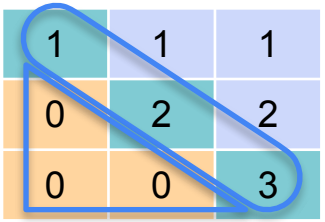

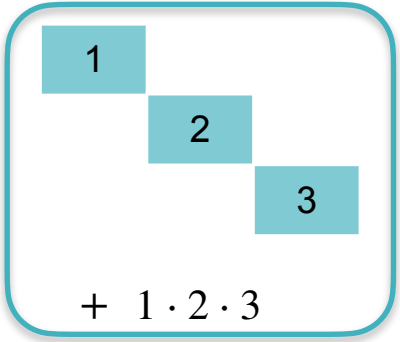

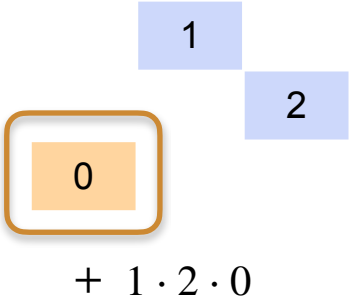

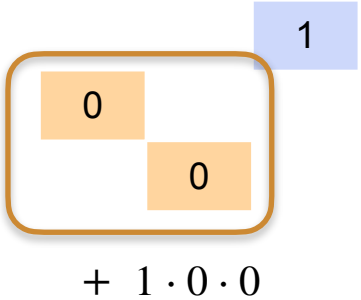

Det = 6+0+0-0-0-0

= 6

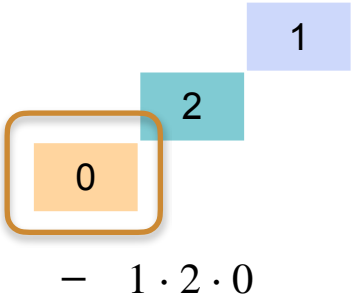

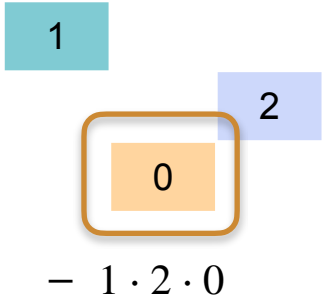

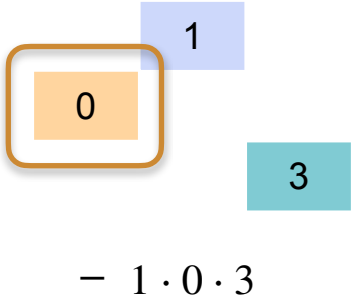

The determinant

1	1	1
0	2	2
0	0	0

The determinant

1	1	1
0	2	2
0	0	0

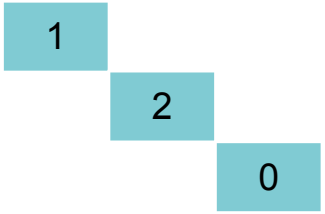

$$+\ 1 \cdot 2 \cdot 0$$

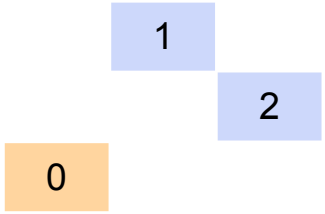

$$+\ 1 \cdot 2 \cdot 0$$

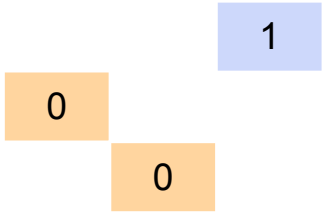

$$+\ 1 \cdot 0 \cdot 0$$

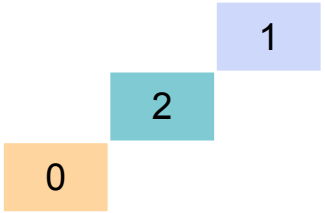

$$-\ 1 \cdot 2 \cdot 0$$

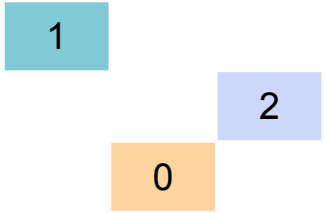

$$-\ 1 \cdot 2 \cdot 0$$

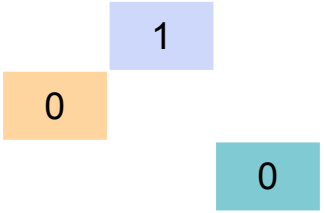

$$-\ 1 \cdot 0 \cdot 0$$

The determinant

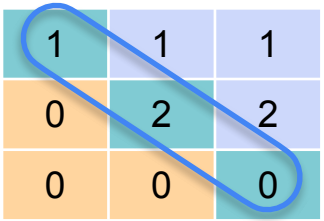

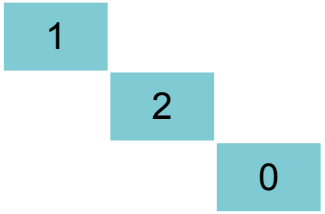

$$+\ 1 \cdot 2 \cdot 0$$

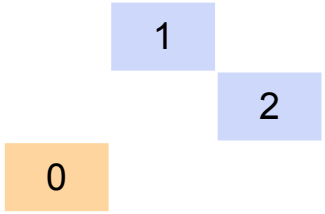

$$+\ 1 \cdot 2 \cdot 0$$

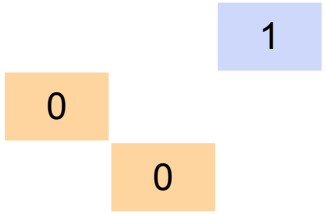

$$+\ 1 \cdot 0 \cdot 0$$

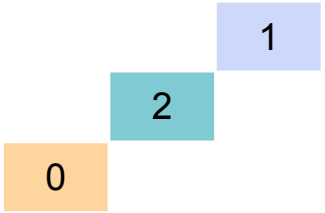

$$-\ 1 \cdot 2 \cdot 0$$

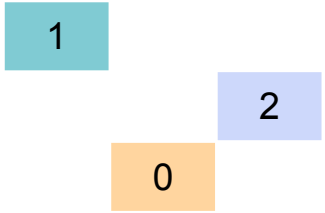

$$-\ 1 \cdot 2 \cdot 0$$

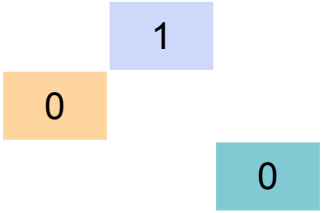

$$-\ 1 \cdot 0 \cdot 0$$

The determinant

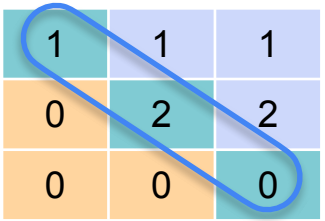

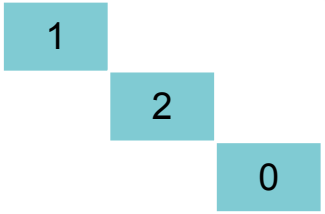

$+ \; 1 \cdot 2 \cdot 0$

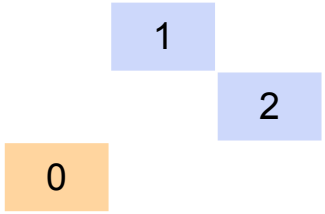

$+ \; 1 \cdot 2 \cdot 0$

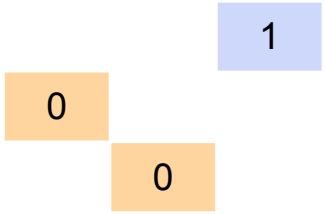

$+ \; 1 \cdot 0 \cdot 0$

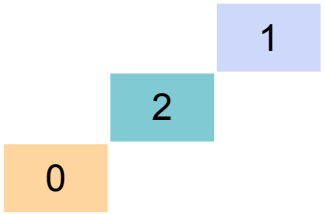

$- \; 1 \cdot 2 \cdot 0$

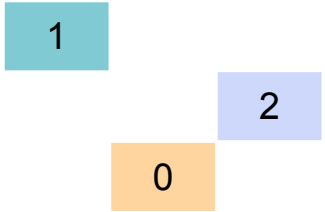

$- \; 1 \cdot 2 \cdot 0$

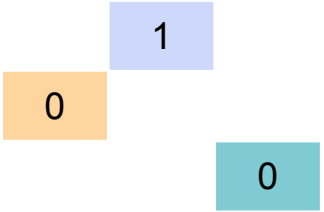

$- \; 1 \cdot 0 \cdot 0$

The determinant

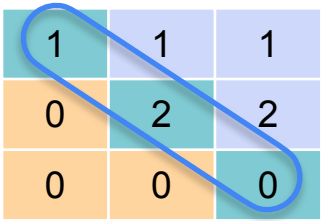

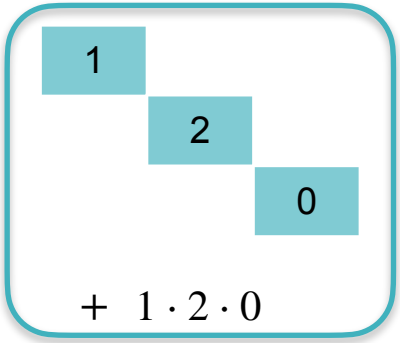

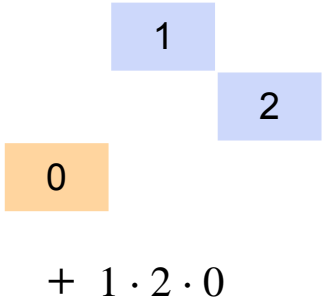

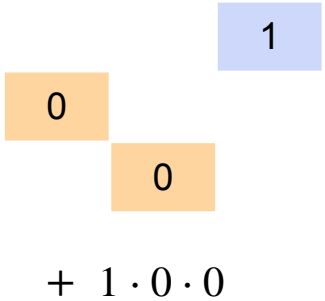

Det = 0+0+0-0-0-0

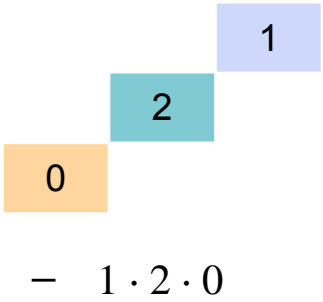

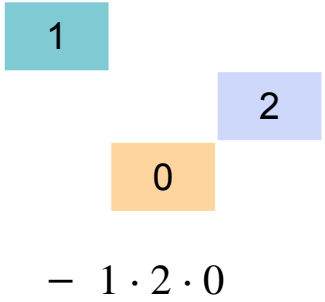

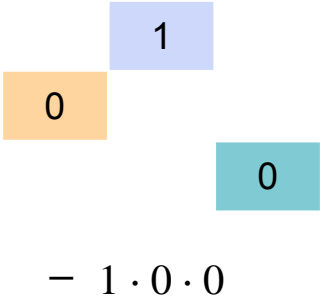

The determinant

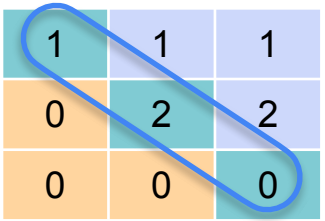

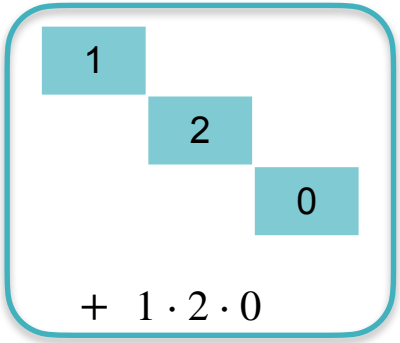

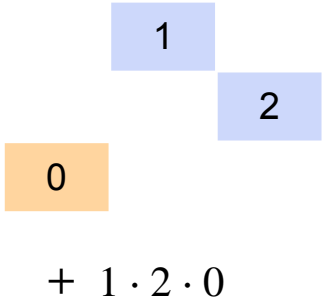

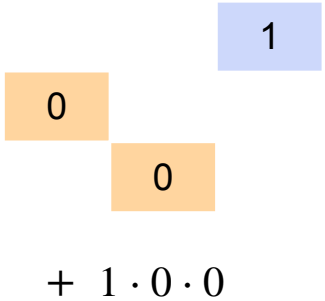

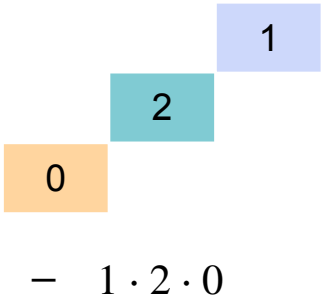

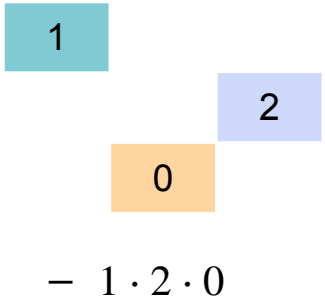

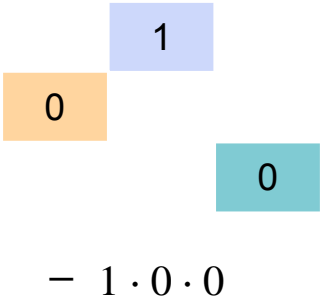

Det = 0+0+0-0-0-0

= 0

DeepLearning.AI

System of Linear Equations

Conclusion