Date:

MUHAMMAD UMAIR
12093
SCD - LAB
BS SE 5 (M)

# PETRI-NETS
## LAB - 10

**Task 1**

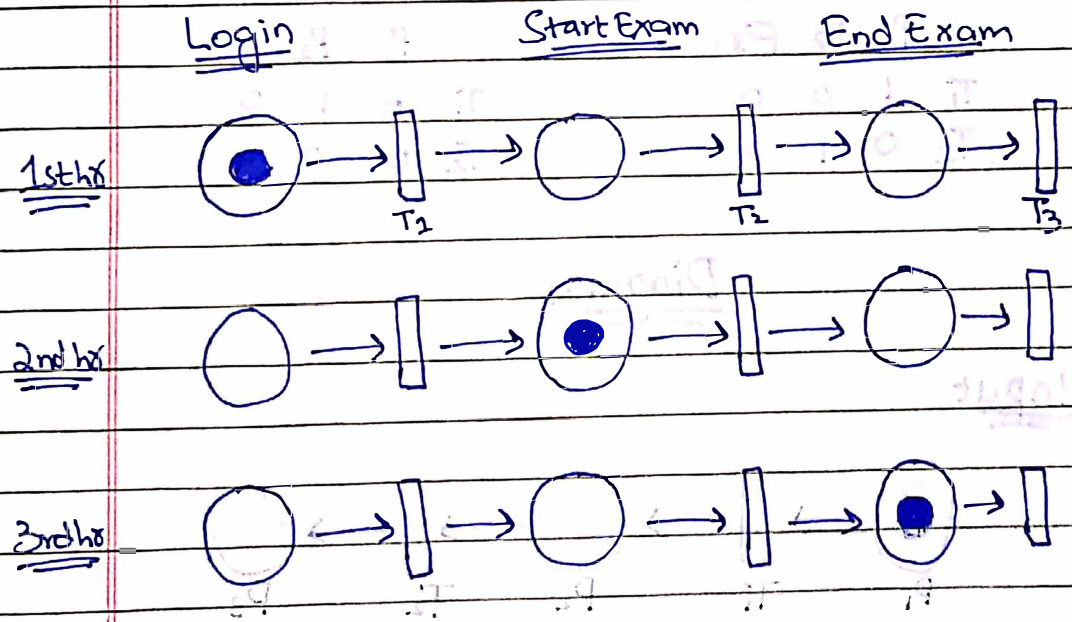

Construct Petri-Nets for online examination system

**Hint:** Total time = 3hrs
Place token after 1 hr

Date:

Input

| | $P_1$ | $P_2$ | $P_3$ |
|---|---|---|---|
| $T_1$ | 1 | 0 | 0 |
| $T_2$ | 0 | 1 | 0 |
| $T_3$ | 0 | 0 | 1 |

Output

| | $P_1$ | $P_2$ | $P_3$ |
|---|---|---|---|
| $T_1$ | 1 | 0 | 0 |
| $T_2$ | 0 | 1 | 0 |
| $T_3$ | 0 | 0 | 1 |

## Task 2

Construct the petri-nets for online exams system via using input & output matrices (Given)

### Question 1

**Input**

| | $P_1$ | $P_2$ | $P_3$ |
|---|---|---|---|
| $T_1$ | 1 | 0 | 0 |
| $T_2$ | 0 | 1 | 0 |

**Output**

| | $P_1$ | $P_2$ | $P_3$ |
|---|---|---|---|
| $T_1$ | 0 | 1 | 0 |
| $T_2$ | 0 | 0 | 1 |

**Diagram**

**Input**

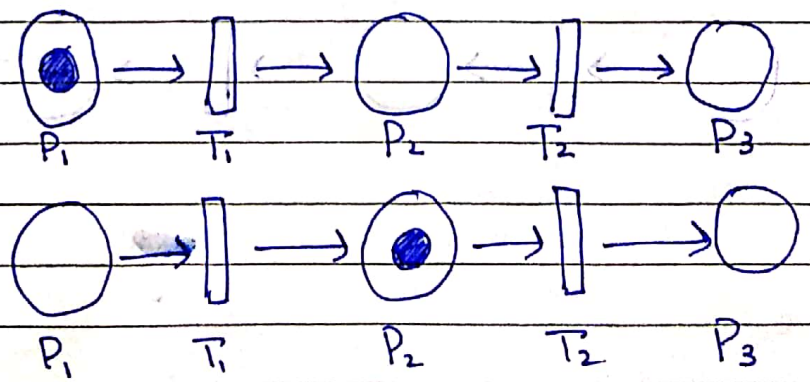

Date:

## Output

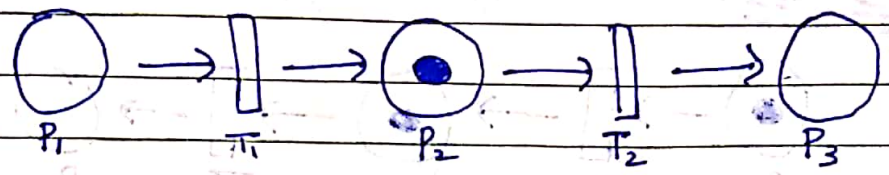


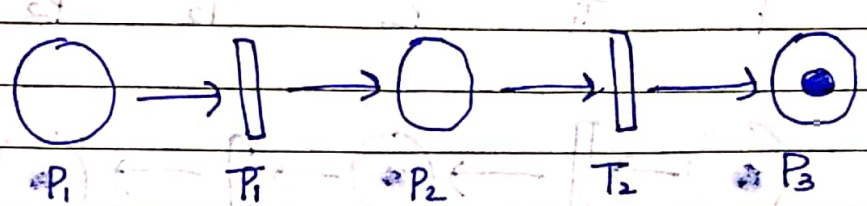


## Question 2

### Input

| | $P_1$ | $P_2$ | $P_3$ |
|---|---|---|---|
| $T_1$ | 1 | 0 | 0 |
| $T_2$ | 0 | 1 | 1 |

### Output

| | $P_1$ | $P_2$ | $P_3$ |
|---|---|---|---|
| $T_1$ | 1 | 1 | 0 |
| $T_2$ | 1 | 1 | 1 |

## Diagrams

### Input

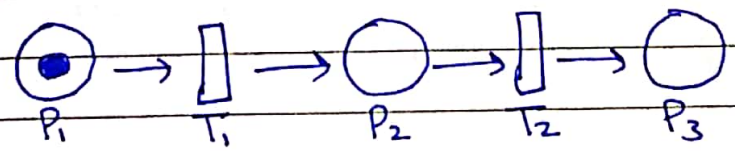


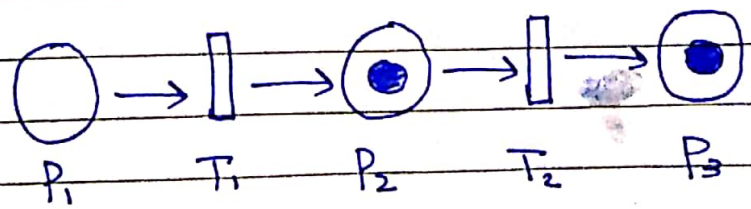

Date:

## Output

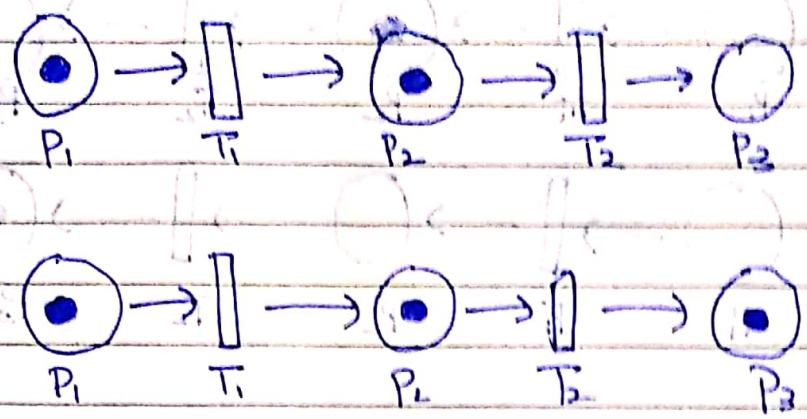