6/8

Draw 8 slashed lines

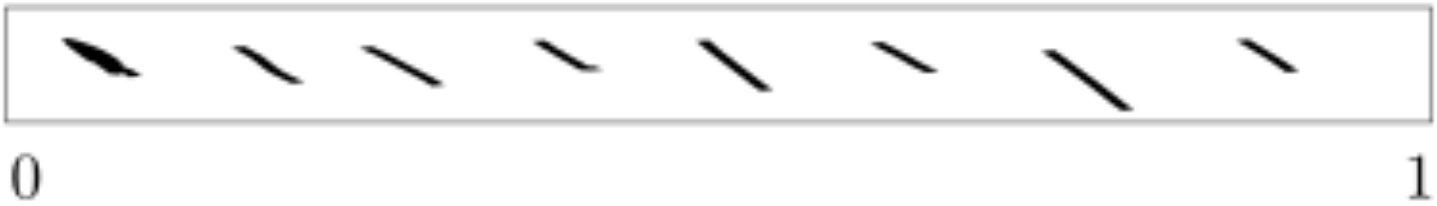

Make an X with 6 of the 8 lines = 6/8

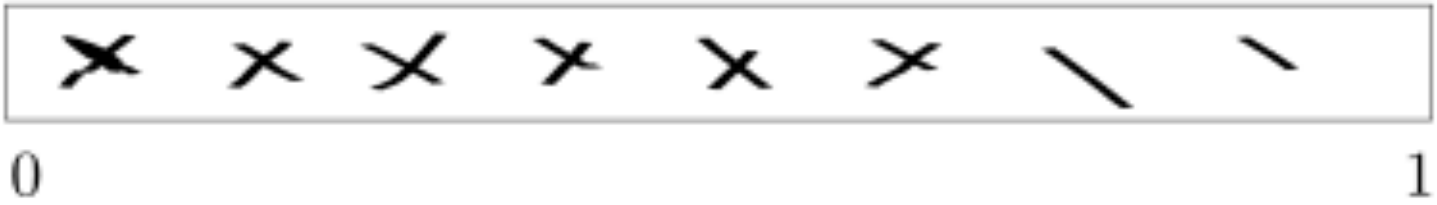

There are fewer slashes than Xs, so group the slashes.

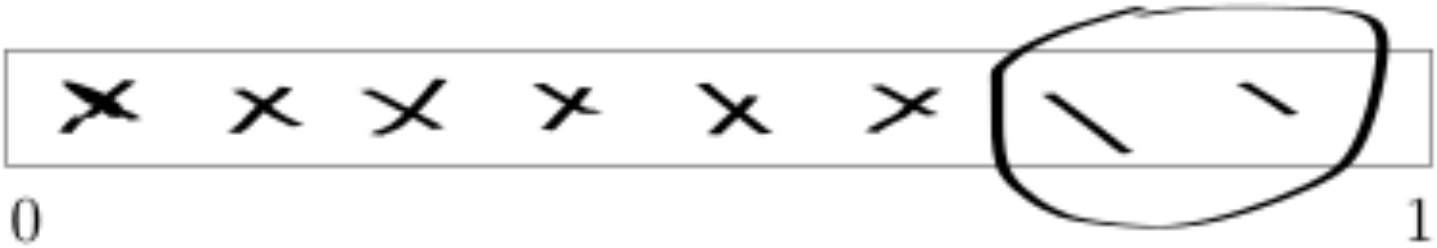

We grouped the slashes in pairs. Group Xs in pairs!

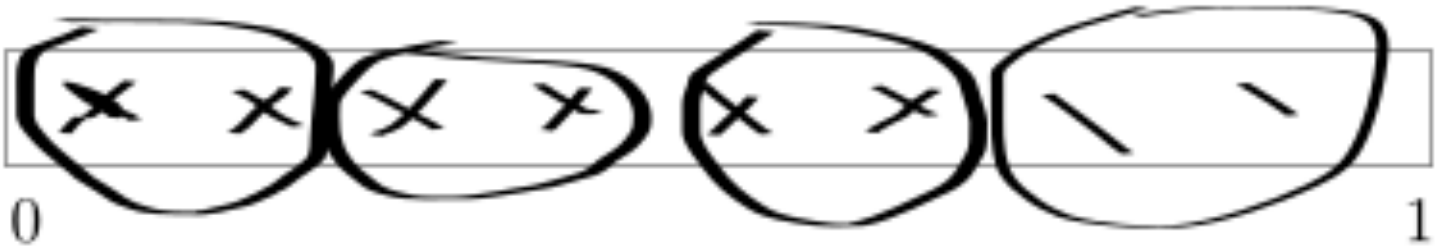

3 of 4 groups are X groups = 3/4

6/18

Draw 18 slashed lines

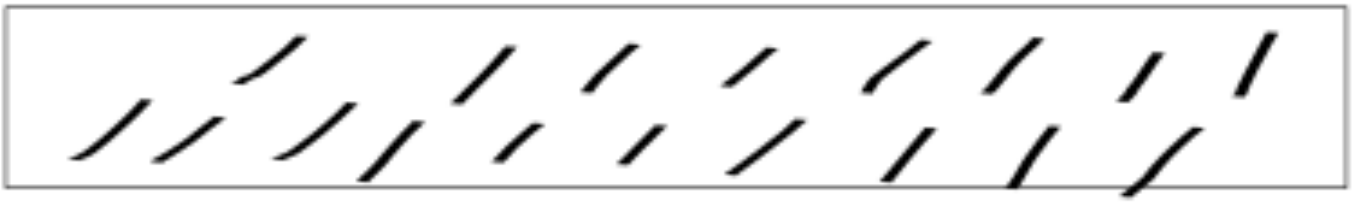

Make an X with 6 of the 18 lines = 6/18

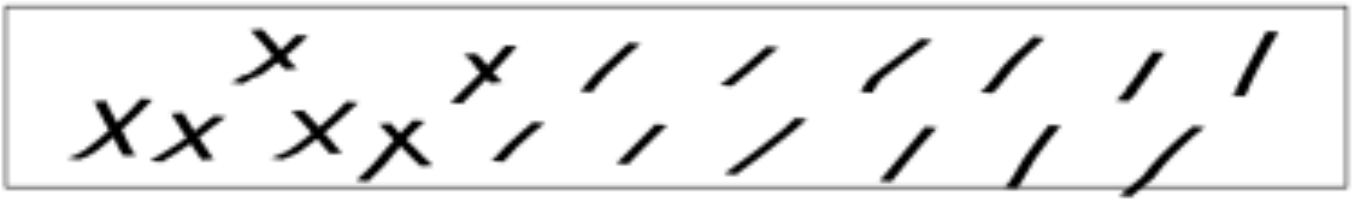

There are fewer Xs than slashes, so group the Xs.

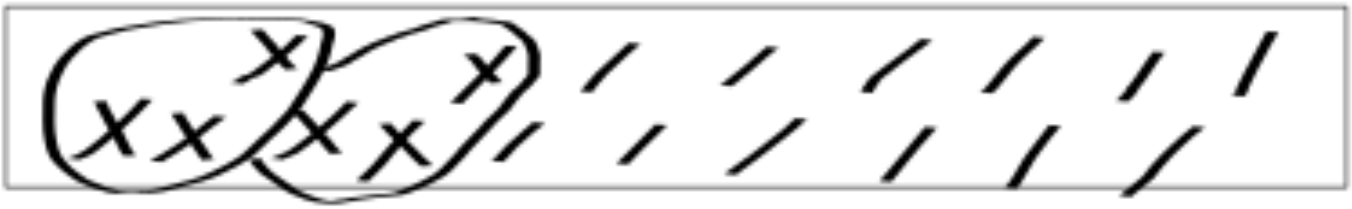

We grouped the Xs in threes. Group slashes in threes!

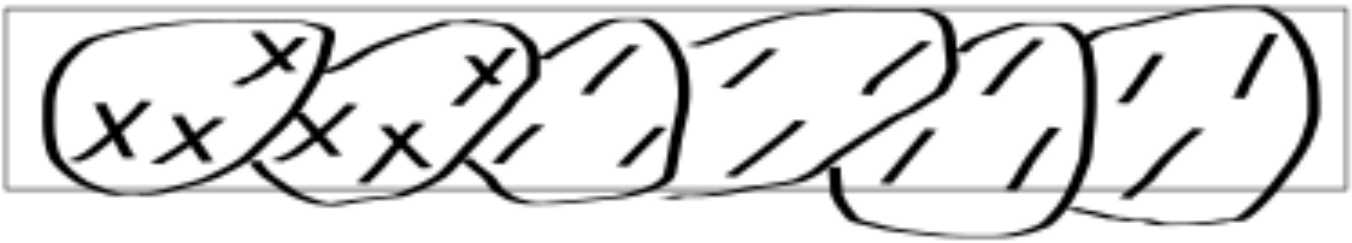

2 of 6 groups are X groups = 2/6

We have more than one X group, try to group more!

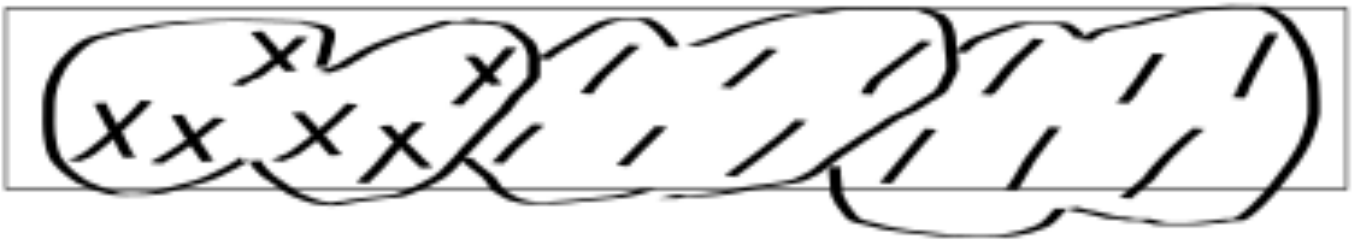

1 of 3 groups is an X group = 1/3