UROSUR

Clínica de Urología Avanzada

MEMORIA

RULETA

TRIVIA

00:30

UROSUR

Clínica de Urología Avanzada

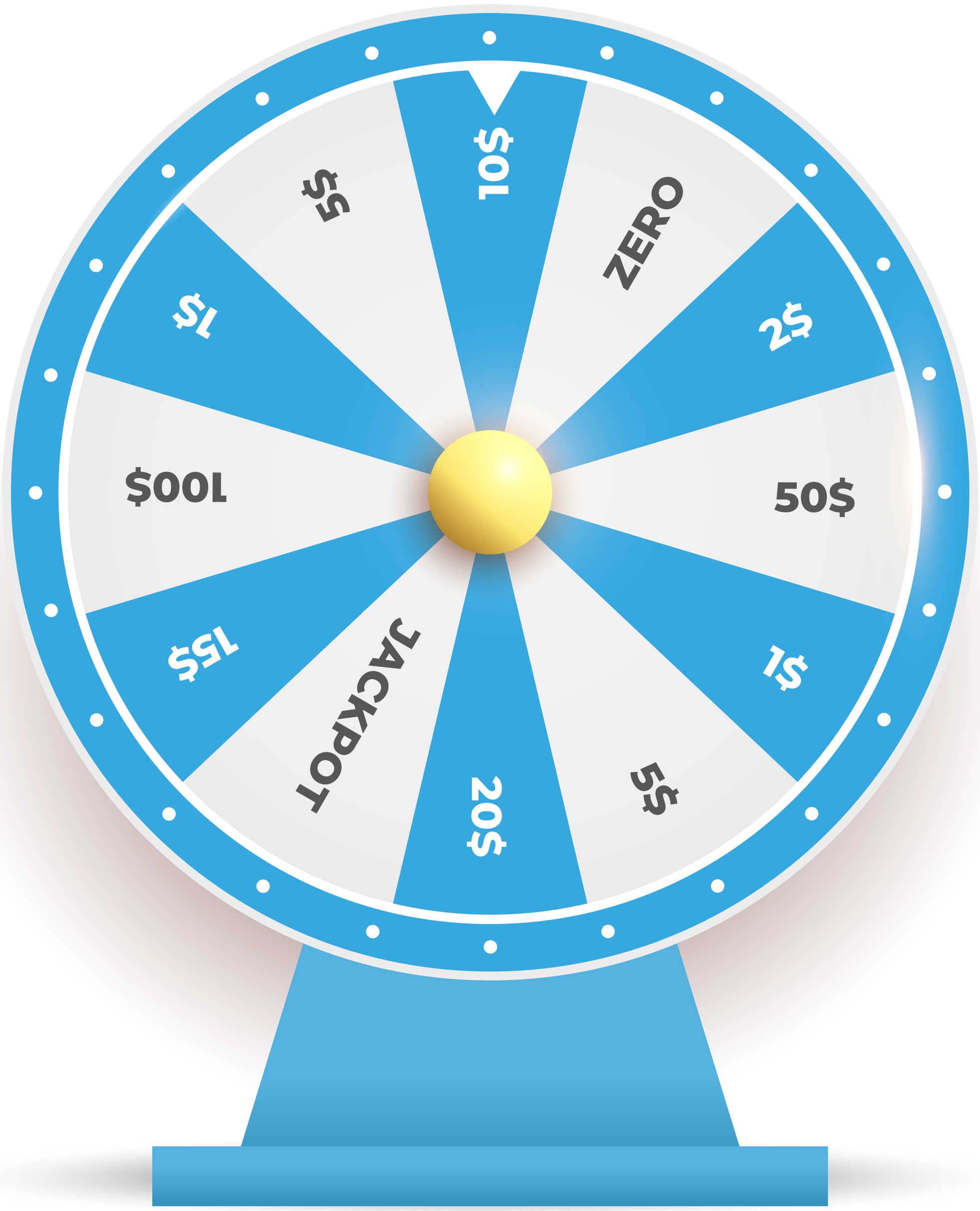

¿Cuál de los siguientes órganos no forma parte del sistema urinario?

a) Riñones

b) Vejiga

c) Estómago

d) Uretra

00:10