Complete the following three descriptions / graphs.

5.

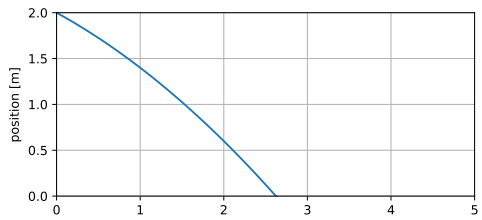

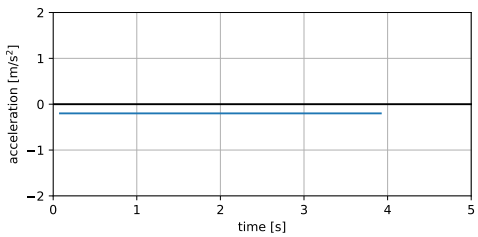

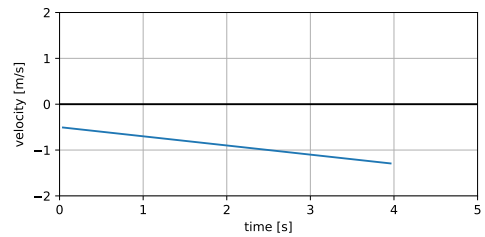

Description of motion:
   Initially move towards the detector, maintain a constant negative acceleration.

6.

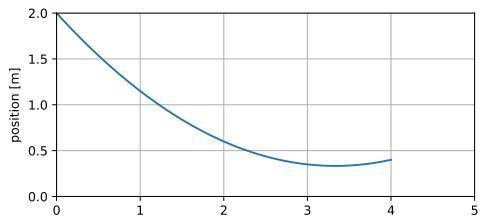

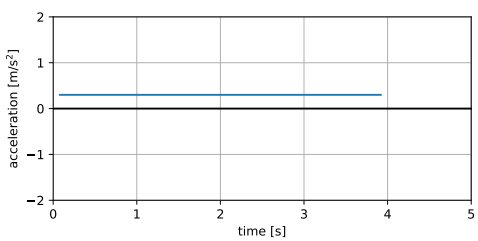

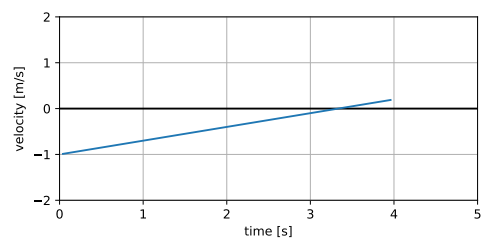

Description of motion:
   Initially moved towards the detector. Maintaining a constant positive acceleration, come to a stop and then start moving away

7.

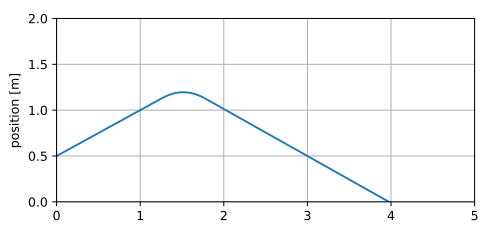

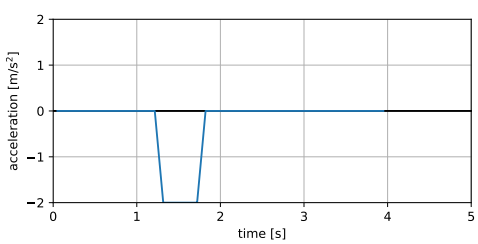

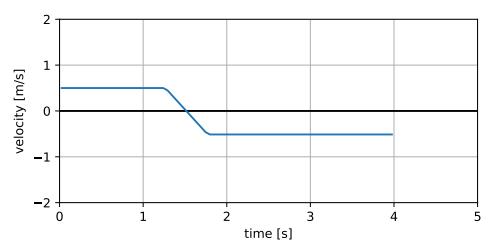

Description of motion: Move away from the detector at constant speed, then slow down, stop and speed up moving toward the detector; then keep moving toward the detector at constant speed.