XAT-2016

QUESTION PAPER

INSTRUCTIONS

- **This test consists of two parts Part A and Part B**

  PART – A

  This part contains 78 questions to be solved in 170 minutes. Part A is divided into the following

  sections:

Section I	Verbal and Logical Ability	– 26 questions
Section II	Decision Making and Analytical Reasoning	– 23 questions
Section III	Quantitative Ability and Data Interpretation	– 29 questions

  PART – B

  This part consists of the following sections to be solved in 40 minutes

Section I – General Awareness	– 25 questions
Section II – Essay Writing	

- Each multi choice questions has five options.
- You are required to answer questions from all the sections in both the parts and expected to maximise scores in each section.
- All multi-choice questions carry equal marks
- There is negative marking of 1/4th of the allotted marks for each incorrect answer for part A. For part B their is no negative marking for incorrect answers.
- General Awareness marks would be used at the time of final selection and not for shotlisting candidates for interview/GD.

Section I: Verbal and Logical Ability

1. "Assumptions are analogous to the basic ingredients in a gourmet recipe. Only the final product of the recipe dictates whether the ingredients suffice……..."
Which of the following is ANALOGOUS to the statement above?

A. Good wine needs no advertisement!

B. The apple never falls far from the tree!

C. All is well that ends well!

D. As you sow, so shall you reap!

E. The Proof of the pudding is in the eating!

2. Read the following poem and answer the question that follows:

I sought a soul in the sea
And found a coral there
Beneath the foam for me
An ocean was all laid hare.

Into my heart's night
Along a narrow way
I groped; and lo! the light,
An infinite land of day.

Which of the following would best capture the ESSENCE of the poem above?

A. What lies 'outside' is always deceptive.

B. Pursue the narrow path and avoid the broadways.

C. External search is futile; explore the inner space for answers.

D. Heart's pathways are broad and clear to find the destination.

E. Light offers sight and insight.

3. Which of the following options best captures the relationship similar to INSPECT: VIVISECT?

A. Enquire: Observe

B. Inquire: Explore

C. Investigate: Interrogate

D. Query: Survey

E. Question: Respond

4. The subject of this book is *knavery, skulduggery, cheating, betrayal, unfairness, crime, sneakiness, malingering, cutting corner, immorality, dishonesty, betrayal, graft, wickedness* and *sin.*

Which of the following options best captures ALL the italicized words above?

A. Aggressive behaviours
B. Illegal behaviours
C. Deviant behaviours
D. Banned behaviours
E. Vetoed behaviours

5. Read the following conversation:

OINOS: I can comprehend you thus far—that certain operations of what we term Nature, or the natural laws, will, under certain conditions, give rise to that which has all the appearance of creation. Shortly before the final overthrow of the earth, there were, I well remember, many very successful experiments in what some philosophers were weak enough to denominate the creation of animalculae.
AGATHOS: The cases of which you speak were, in fact, instances of the secondary creation—and of the only species of creation which has ever been, since the first word spoke into existence the first law.
Which of the following options CANNOT be DEFINITELY inferred based on the above conversation?

A. Agathos was explaining something related to creation to Oinos.
B. At the time of conversation there was nothing called Earth.
C. The creation of animalculae is a natural law.
D. Natural laws are creations of philosophers.
E. Law is a spoken word.

6. Consider the two related statements below:

Statement I: Offices and positions for the marginalized sections-should be open to those with greater savings among them.
Statement IL Offices and positions must be open to everyone based on the principle of fair opportunity.

Which of the following is true?

A. Statement I assumes that the marginalized sections are incapable of saving.
B. Statement II assumes that all citizens are equally exposed to all opportunities.
C. Statement II contradicts meritocracy.

D. Statement II assumes that all citizens are equally intelligent.

E. Statement I assumes that the marginalized sections always depend on subsidies.

7. This season will pass. The Prime Minister may not win Lok Sabha elections, or she may; she may not continue as Prime Minister, or she may. The country will survive whatever the texture of politics in this decade or the next.

Which of the following, IF TRUE, will BEST reinforce the author's view?

A. The survival of any Prime Minister is dependent on the country's economic growth.

B. The country has a vibrant young working population.

C. The survival of the country depends on a dynamic, growth-oriented Prime Minister, not on the texture of politics.

D. The previous season had also witnessed similar political uncertainty.

E. The survival of the Prime Minister is dependent on the political texture of the country.

8. ... there is a degree of convergence in the definition of trust which can be summarized as follows: Trust is a particular level of the subjective probability with which an agent assesses that another agent or group of agents will perform a particular action. When we say we trust someone or that someone is trustworthy, we implicitly mean that the probability that he will perform an action that is beneficial to us ....

Which of the following statements BEST COMPLETES the passage above?

A. is high enough for us to find out if he will cheat us.

B. is high enough for us to consider engaging in some form of cooperation with him.

C. is low enough for him not to engage in negative behaviour against us.

D. is high enough for us not to build defences against his possible aggression.

E. is low enough for us to attack him.

9. The FIRST and the LAST sentences of the paragraph are numbered 1 & 6. The others, labelled as P, Q, R and S are given below:

1. Suppose I know someone. Smith.

P. One day you come to me and say: "Smith is in Cambridge."

Q. I inquire, and find you stood at Guildhall and saw at the other end a man and said: "That was Smith."

R. I'd say: "Listen. This isn't sufficient evidence."

S. I've heard that he has been killed in a battle in this war.

6. If we had a fair amount of evidence he was killed I would try to make you say that you're being credulous.

Which of the following combinations is the MOST LOGICALLY ORDERED?

A. 1SPQR6 B. 1RSPQ6 C. 1PRSQ6

D. 1QSRP6 E. 1RQPS6

10. The FIRST and the LAST sentences of the paragraph are numbered 1 & 6. The others, labelled as P, Q, R and S are given below:

1. The word "symmetry" is used here with a special meaning, and therefore needs to be defined.

P. For instance, if we look at a vase that is left-and-right symmetrical, then turn it 180° around the vertical axis, it looks the same.

Q. When we have a picture symmetrical, one side is somehow the same as the other side.

R. When is a thing symmetrical - how can we define it?

S. Professor Hermann Weyl has given this definition of symmetry: a thing is symmetrical if one can subject it to a certain operation and it appears exactly the same after operation.

6. We shall adopt the definition of symmetry in Weyl's more general form, and in that form we shall discuss symmetry of physical laws.

Which of the following combinations is the MOST LOGICALLY ORDERED?

A. 1PQRS6 B. 1QRSP6 C. 1RQPS6

D. 1RQSP6 E. 1SPQR6

11. In recent past, Indian football team has lost most of the matches in international football tournaments. The most successful coaches in Indian club football tournaments are from Latin American countries. In most of the Latin American countries, football is more popular sport than cricket.

From the passage above, choose the correct option:

A. It can be DEFINITELY concluded that "In India, cricket is more popular than football".

B. It can be DEFINITELY concluded that "Most Latin American countries are successful at football".

C. It can be DEFINITELY concluded that "In recent past, coaches of Indian football teams are not from Latin America".

D. It can be DEFINITELY concluded that "European football coaches are less successful than their Latin American counterparts for Indian national team".

E. It cannot be DEFINITELY concluded that "The more popular a sport the better the chance of producing a successful coach in that sport".

12. Choose the best pronunciation of the word, Sobriquet, from the following options:

A. soh-bruh-key B. suub-rry-ka C. sob-bee-ri-kwet

D. soub-rick-kaat E. Sobb-rik-kwet

Analyse the following passage and provide appropriate answers for the questions 13-15 that follow:

Advances in economic theory in the 1970s and 1980s illuminated the limits of markets; they showed that unfettered markets do not lead to economic efficiency whenever information is imperfect or markets are missing (for instance, good insurance markets to cover the key risks confronting individuals). And information is always imperfect and markets are always incomplete. Nor do markets, by themselves, necessarily lead to economic efficiency when the task of a country is to absorb new technology, to close the "knowledge gap": a central feature of development. Today, most academic economists agree that markets, by themselves, do not lead to efficiency; the question is whether government can improve matters.

While it is difficult for economists to perform experiments to test their theories, as a chemist or a physicist might, the world provides a vast array of natural experiments as dozens of countries try different strategies. Unfortunately, because each country differs in its history and circumstances and in the myriad of details in the policies - and details do matter - it is often difficult to get a clear interpretation. What is clear, however, is that there have been marked differences in performance, that the most successful countries have been those in Asia, and that in most of the Asian countries, government played a very active role. As we look more carefully at the effects of particular policies, these conclusions are reinforced: there is a remarkable congruence between what economic theory says government should do and what the East Asian governments actually did. By the same token, the economic theories based on imperfect information and incomplete risk markets that predicted that the free flow of short-term capital - a key feature of market fundamentalist policies - would produce not growth but instability have also been borne out.

13. ".. .whether government can improve matters". Here 'matters' indicates

A. Economic efficiency B. Information imperfectness

C. Knowledge gaps D. Good insurance markets

E. Incomplete risk markets

ims Trusted for Success

14. Which of the following options CANNOT be inferred from the above passage?

A. Free flow of short-term capital might fail to ensure economic growth.

B. Insurance market is a proof that 'markets, by themselves, do not lead to efficiency'.

C. It is difficult to interpret the success of economic policies of Asian countries.

D. Technology can impede market efficiency.

E. State intervention and imperfect information can never go hand-in-hand.

15. Which of the following statements BEST captures the ESSENCE of the two paragraphs in the above passage?

A. Paragraph I and Paragraph II are parallel arguments that are unrelated.

B. Paragraph I describes markets in general whereas Paragraph II describes market failures in Asian economies in particular.

C. Paragraph I explains why markets fail. Paragraph II spells out why market based economic theories fail to explain success of Asian economies.

D. Paragraph I raises question and Paragraph II answers it.

E. Paragraph I states an economic theory and Paragraph II cites a natural experiment to disprove it.

Analyse the following passage and provide appropriate answers for the questions 16-19 that follow:

An effective way of describing what interpersonal communication is or is not, is perhaps to capture the underlying beliefs using specific game analogies.

Communication as Bowling: The bowling model of message delivery is probably the most widely held view of communication. I think that's unfortunate. This model sees the bowler as the sender, who delivers the ball, which is the message. As it rolls down the lane (the channel), clutter on the boards (noise) may deflect the ball (the message). Yet if it is aimed well, the ball strikes the passive pins (the target audience) with a predictable effect. In this one-way model of communication, the speaker (bowler) must take care to select a precisely crafted message (ball) and practice diligently to deliver it the same way every time. Of course, that makes sense only if target listeners are interchangeable, static pins waiting to be bowled over by our words—which they aren't.

This has led some observers to propose an interactive model of interpersonal communication.
Communication as Ping-Pong: Unlike bowling, Ping-Pong is not a solo game. This fact alone makes it a better analogy for interpersonal communication. One party puts the conversational ball in play, and the other gets into position to receive. It takes more concentration and skill to receive than to serve because while the speaker (server) knows where the message is going, the listener (receiver) doesn't. Like a verbal or nonverbal message, the ball may appear straightforward yet have a deceptive spin. Ping-Pong is a back-and-forth game; players switch roles continuously. One moment the person

holding the paddle is an initiator; the next second the same player is a responder, gauging the effectiveness of his or her shot by the way the ball comes back. The repeated adjustment essential for good play closely parallels the feedback process described in a number of interpersonal communication theories.

Communication as Dumb Charades The game of charades best captures the simultaneous and collaborative nature of interpersonal communication. A charade is neither an action, like bowling a strike, nor an interaction, like a rally in Ping-Pong. It's a transaction.
Charades is a mutual game; the actual play is cooperative. One member draws a title or slogan from a batch of possibilities and then tries to act it out visually for teammates in a silent mini drama. The goal is to get at least one partner to say the exact words that are on the slip of paper. Of course, the actor is prohibited from talking out loud. Suppose you drew the saying "God helps those who help themselves." For God you might try folding your hands and gazing upward. For helps you could act out offering a helping hand or giving a leg-up boost over a fence. By pointing at a number of real or imaginary people you may elicit a response of them, and by this point a partner may shout out, "God helps those who help themselves." Success.

Like charades, interpersonal communication is a mutual, on-going process of sending, receiving, and adapting verbal and nonverbal messages with another person to create and alter the images in both of our minds. Communication between us begins when there is some overlap between two images, and is effective to the extent that overlap increases. But even if our mental pictures are congruent, communication will be partial as long as we interpret them differently. The idea that "God helps those who help themselves" could strike one person as a hollow promise, while the other might regard it as a divine stamp of approval for hard work.

Dumb Charade goes beyond the simplistic analogy of bowling and ping pong. It views interpersonal communications as a complex transaction in which overlapping messages simultaneously affect and are affected by the other person and multiple other factors.

16. The meaning CLOSEST to 'interchangeable' in the 'Communication as Bowling' paragraph is:

    A. Complementary B. Contiguous C. Conforming

    D. Compatible E. Comparable

17. Which of the following options is the CLOSEST to the necessary condition of communication?

    A. Threshold overlap of shared images B. Simultaneous exchange

    C. Ability to stimulate affect D. Ability to enact a drama

    E. Ability to elicit a response

18. The two inherent LIMITATIONS of Ping-Pong as a metaphor for communication are:

A. It is governed by conventions with possibility for appeal; it has clear rules.

B. The operating model is win-lose because only one individual or team can win; the receiver can always predict the spin.

C. The number of players is limited as very few can be meaningfully engaged at a time; the rules of the game are fixed by the regulators.

D. It demands more skills of the receiver than of the speaker; it is as passive as bowling.

E. Real life communications is like Dumb Charade with multiple players; there are multiple balls used in Dumb Charade.

19. Action, interaction and transaction is CLOSEST to:

A. Advertising, Buyer negotiating with a seller. Bidding for a player in Indian Premier League.

B. Preparing an election manifesto. Addressing a public gathering. Engaging in door to door canvassing.

C. Preparing for MBA entrance exam. Writing the MBA entrance exam. Facing an interview for business school.

D. Applying for learner licence. Negotiating with a driving school. Driving a Car.

E. Negotiating overseas posting. Applying for visa, Undertaking a journey.

Analyse the following passage and provide appropriate answers for the questions 20-22 that follow:

Each piece, or part, of the whole of nature is always merely an approximation to the complete truth, or the complete truth so far as we know it. In fact, everything we know is only some kind of approximation, because we know that we do not know all the laws as yet. Therefore, things must be learned only to be unlearned again or, more likely, to be corrected.

The principle of science, the definition, almost, is the following: The test of all knowledge is experiment. Experiment is the sole judge of scientific "truth." But what is the source of knowledge? Where do the laws that are to be tested come from? Experiment, itself, helps to produce these laws, in the sense that it gives us hints. But also needed is imagination to create from these hints the great generalizations—to guess at the wonderful, simple, but very .strange patterns beneath them all, and then to experiment to check again whether we have made the right guess. This imagining process is so difficult that there is a division of ' labour in physics: there are theoretical physicists who imagine, deduce, and guess at new laws, but do not experiment; and then there are experimental physicists who experiment, imagine, deduce, and guess.

We said that the laws of nature are approximate: that we first find the "wrong" ones, and then we find the "right" ones. Now, how can an experiment be "wrong"? First, in a trivial way: the apparatus can be

faulty and you did not notice. But these things are easily fixed and checked back and forth. So without snatching at such minor things, how can the results of an experiment be wrong? Only by being inaccurate. For example, the mass of an object never seems to change; a spinning top has the same weight as a still one. So a "law" was invented: mass is constant, independent of speed. That "law" is now found to be incorrect. Mass is found to increase with velocity, but appreciable increase requires velocities near that of light. A true law is: if an object moves with a speed of less than one hundred miles a second the mass is constant to within one part in a million. In some such approximate form this is a correct law. So in practice one might think that the new law makes no significant difference. Well, yes and no. For ordinary speeds we can certainly forget it and use the simple constant mass law as a good approximation. But for high speeds we are wrong, and the higher the speed, the more wrong we are.

Finally, and most interesting, philosophically we are completely wrong with the approximate law. Our entire picture of the world has to be altered even though the mass changes only by a little bit. This is a very peculiar thing about the philosophy, or the ideas, behind the laws. Even a very small effect sometimes requires profound changes to our ideas.

20. Which of the following options is DEFINITELY NOT an approximation to the complete truth?

A. I know that I know.
B. I know that I do not know.
C. I know what I know.
D. I know what I do not know.
E. I know that others do not know.

21. Consider the two statements from the passage:

Statement I: The mass of an object never seems to change. Statement II: Mass is found to increase with velocity.

Which of the following options CANNOT be concluded from the above passage?

A. Both statements I and II are approximation to the complete truth.
B. Both statements I and II are complete truth so far as we know,
C. Statement I is an approximation to the complete truth hut Statement II is complete truth.
D. Statement I reveals that experimental physicists who imagine, deduce, and guess are philosophically wrong.
E. Statement II shows that theoretical physicists can pinpoint the shortcomings of experimental physicists.

22. 'Big Bang' is a popular theory related to the origin of the universe. It states that the universe was the outcome of a big bang that released enormous energy.

Which of the following is the MOST PROBABLE inference about the big bang theory?

A. Big Bang Theory was first proposed by experimental physicists.

B. Big Bang Theory was first proposed by theoretical physicists.

C. Big Bang Theory was first proposed by experimental physicists and then deduced by theoretical physicists.

D. Philosophers got the Big Bang theory wrong.

E. Big Bang theory is not an approximation of the complete truth.

Analyse the following passage and provide appropriate answers for the questions 23-26 that follow:

The base of Objectivism according to Ayan Rand is explicit: "Existence exists—and the act of grasping that statement implies two corollary axioms: that something exists which one perceives and that one exists possessing consciousness, consciousness being the faculty of perceiving that which exists."

Existence and consciousness are facts implicit in every perception. They are the base of all knowledge (and the precondition of proof): knowledge presupposes something to know and someone to know it. They are absolutes which cannot be questioned or escaped: every human utterance, including the denial of these axioms, implies their use and acceptance. The third axiom at the base of knowledge—an axiom true, in Aristotle's words, of "being qua being"—is the Law of Identity. This law defines the essence of existence: to be is to be something, a thing is what it is; and leads to the fundamental principle of all action, the law of causality. The law of causality states that a thing's actions are determined not by chance, but by its nature, i.e., by what it is.

It is important to observe the interrelation of these three axioms. Existence is the first axiom. The universe exists independent of consciousness. Man is able to adapt his background to his own requirements, but "Nature, to be commanded, must be obeyed" (Francis Bacon). There is no mental process that can change the laws of nature or erase facts. The function of consciousness is not to create reality, but to apprehend it. "Existence is Identity, Consciousness is Identification."

23. Which of the following is DEFINITELY CORRECT according to the passage:

A. Only what can be perceived exists.

B. What exists is perceived.

C. All that exists does not have consciousness.

D. Consciousness makes perception of being possible.

E. Something to be known and someone to know are the *conditio sine qua non* for existence.

24. Which of the following is the ESSENCE of 'The law of Causality'?

A. To be is to be something; 'being qua being'.

B. Wishing to become something else denies the nature of that being.

C. The law of identity is the same as the law of causality.

D. Essence of existence.

E. Actions of a being are determined by its nature.

25. Which of the following can be best captured as 'Identity' and 'Identification'?

A. College as identity; perception of cultural events as identification.

B. Twitter as identity; perception of Twitter as identification.

C. Government as identity; perception of taxation of citizens as identification.

D. Marriage as identity; perception of children as identification.

E. MBA as identity; perception of campus placement as identification.

26. The author would interpret Francis Bacon's "Nature, to be commanded, must be obeyed" as:

A. Reality should not to be modified or escaped but faced.

B. Man's existence depends on nature's whims.

C. Essentially and objectively nature is superior to humans.

D. Obstacles are better circumvented than confronted.

E. Before channeling nature one, must first comply with it.

Section II: DECISION MAKING

Analyse the following caselet and answer the questions 27-28 that follow:

The City of Yashmund is served by licensed taxis operating on officially sanctioned metered rates and driven by licensed drivers who do not own the taxis but pay a monthly rent to the taxi-owners. Shaliesh Nair, the mayor of Yashmund, perceived that most of these taxis do not offer sufficient comfort and safety to passengers.

27. The Mayor wants the owners and drivers to care about comfort.
Which of the following decisions, IF TAKEN, is MOST LIKELY to increase the comfort levels of passengers?

A. The mayor issues a guideline that taxis will be randomly inspected by the police for the comfort level.

B. The mayor ensures banks grant drivers loans to own cars. Owner driven cars generally offer greater comfort.

C. The mayor introduces licensing of air-conditioned taxis which can charge increased rates to the rich customers.

D. The mayor introduces a feedback system that records passenger satisfaction with comfort levels; this will affect renewal of annual taxi license.

E. The mayor permits doubling metered rates which will ensure enhanced income for owners to invest in greater comfort.

28. The mayor wants to involve the car owners in finding a solution to the problem of comfort and safety. He is concerned that the customers may not be willing to pay more for safety.

Which of the options below is MOST LIKELY to convince the owners?

A. The taxi owners who clear comfort-inspection can charge higher rentals from the drivers and drivers with impeccable safety record can charge the same from customers.

B. The taxis that clear comfort-inspection can charge 25% above the metered rates; studies have shown that customers are willing to pay around 18% extra for comfort.'

C. If a taxi owner has a consistent record of comfort and safety the government will subsidize a second loan.

D. Taxis can charge 25% more if they clear comfort-inspection. However, owners of the taxis found compromising on safety will be jailed.

E. Taxis that pass comfort-inspection test can charge 25% more. Should they violate any traffic rule this privilege would be withdrawn.

Analyse the following caselet and answer the questions 29-30 that follow:

Chatterjee, the MLA of Trikathapur, owes his election success to his close friend and businessman Ghosh. The victory had appeared unlikely for Chatterjee after the arrival of Bhowmick, a budding politician with hordes of money. However, his clean image along with Ghosh's-money ensured Chatterjee's resounding victory.

29. After the elections, Ghosh requested Chatterjee to sanction the land adjoining his factory, for expansion. However, the requested government land was a green belt reducing harmful pollution from the factory.

    Which of the following is the BEST option for Chatterjee in these circumstances?

    A. Chatterjee should approve the sale only after Ghosh plants a large number of trees around the factory and the city.

    B. Chatterjee should oblige Ghosh provided he recruits 20 locals as his employees on condition that they plant and maintain a tree each-in their locality.

    C. As Ghosh is paying market rates Chatterjee should approve the sale with no riders.

    D. Chatterjee should approve the sale and ensure that the green belt is shifted to a different tract of land outside the city, purchased from the proceeds of the sale.

    E. Chatterjee should unconditionally approve the transfer of the land to Ghosh as a token of gratitude.

30. Inspired by Bhowmick's manifesto, Chatterjee is contemplating a green policy which can adversely affect Ghosh's business interests.

    Which of the following actions from Ghosh is likely to convince Chatterjee NOT to pursue this policy?

    A. Request Chatterjee to defer implementation of the green policy by 3 years, the time needed to make his factory green.

    B. Remind Chatterjee that it is for his clean image that people voted him and not for Bhowmick's green policy.

    C. Warn Chatterjee that all industrialists will turn against him and despite his clean image he may be hated by the industry.

    D. Appeal to Chatterjee's sympathy citing the potential loss his business will suffer if the policy were to be implemented.

    E. Threaten Chatterjee that he should not take his loyalty for granted as Bhowmick has invited him to join his party.

Analyse the following caselet and answer the questions 31-33 that follow:

Indian Institute of Research is a Government-established body to promote research. In ' addition to helping in policy making, it also provides free online access to all the articles to the public. It has a mission of publishing high quality research articles. Till 2010, the publication of articles was very slow because there was no incentive for researchers to publish. Researchers stuck to the mandatory one article a year. Most of the researchers engaged in offering consultancy and earned extra income. Since its inception, the institute was considered the best place for cutting edge research. The new director of the institute was not happy with the work done by researchers in silo and came out with a new research policy in 2013 to increase research output and improve collaboration among researchers. It was decided that extra benefits would be offered to researchers with new publications. As a result, the number of research articles increased fourfold in 2014. At the 2015 annual audit, an objection was raised against the new benefits scheme. Auditors' were not happy with increased expenses towards remuneration for researchers. Further, the Government opined that the publication was itself a reward and hence researchers need be paid nothing extra. The director tried to defend his policy but the response from the government was not encouraging.
Note: Auditors role is to verify accounts.

31. The following facts were observed by an analytics team hired by the government to study the extant situation.

    1. There was a four-fold increase in the number of researchers leaving the organization in 2014.
    2. A researcher died while on duty.
    3. The quality of articles published declined substantially.
    4. The average number of people accessing an article decreased by 2%.

    Which of the following options would justify the government's intention to DISCONTINUE the scheme?

    A. 1 and 2 B. 2 and 3 C. 3 only
    D. 4 only E. 3 and 4

32. The director still wanted to persuade the government to review its stand. He had framed the following arguments:

    1. Most famous researchers in the world are also the highest paid.
    2. American institute of research gives extra benefits to its scientists.
    3. This year's highest paid researcher had won the Nobel Prize last year.

    Considering the Government to be reasonable which of the following options is UNLIKELY to convince the Government?

    A. 1 and 2 B. 2 only C. 2 and 3

D. 1 and 3 E. 1, 2 and 3

33. The director wanted to promote good decision making at Indian Institute of Research. A few trusted colleagues offered the following suggestions:

1. Auditors need not be allowed to object to extra benefits schemes.
2. Auditors need not pin-point sudden increase in expenditure.
3. Auditors need not be consulted before taking any policy level decision.

Which of the following combination of options should the director agree THE MOST with?

A. 1 and 2 B. 2 only C. 2 and 3
D. 1 and 3 E. 1, 2 and 3

Analyse the following caselet and answer the questions 34-35 that follow:

Kamal Chinnappa, Vimal Rao, Ganesh Krishnan and Dinesh Kumar own a saloon each on the Barbil street. They are the only hairdressers on that street. Each of them offered three services viz. haircut, shaving and hair-dye. One evening, all four of them met in a nearby tea-stall and agreed to charge Rs. 100 for any of the three services (haircut, shave and hair-dye) on weekdays. They also agreed to increase this rate to Rs. 115 on weekends and holidays. All verbally decided to implement the agreement.

34. The following day Kamal, being the most competent hairdresser on the street, was contemplating charging higher than agreed upon price.

Which of the following would enable him to charge more with minimal violation of the agreement?

A. He should introduce a new and specialized service at Rs. 130.
B. He should open another shop on the same street and charge Rs. 150.
C. He should charge Rs. 130 for those wanting to jump the queue.
D. He should charge Rs. 115 for a service to a particular customer and give the next service free.
E. He should open his shop two hours before others and close it two hours after.

35. Vimal relies heavily on a bunch of loyal customers. He is concerned about retaining them.

Which of the following options should he choose if he does not want to violate the agreement?

Trusted for Success

A. He should charge differential rates for loyal customers.

B. He should charge the loyal customers lower.

C. He should make every third visit free for his loyal customers.

D. He should charge all the agreed upon price.

E. He should allow his loyal customers to jump the queue.

Analyse the following caselet and answer the questions 36-38 that follow:

Six people working at the Bengaluru office of Simsys are planning to buy flats at a real estate project at Whitefield. Their preferences are listed below:

Person	Designation	First Preference	Second Preference	Third Preference
Bhatia	Vice President	Ground floor flat	Price < Rs.50 lacs.	Shopping mall within 5 km.
Patel	Client Relationship Manager	Distance to office < 10 km.	Recreation Club	
Khan	Project Manager	Recreation Club	Place for morning walk	Car parking
Singh	Senior Software Engineer	Shopping mall within 15 km.	Price < ₹s.30 lacs.	Place for morning walk
Yadav	Assistant Software Engineer	Price < Rs. 50 lacs.	Distance to office < 10 km.	
Lingdo	Assistant Software Engineer	Recreation club		

They have identified 7 real estate projects with following facilities available (marked with √):

Real Estate Project	M	N	O	P	Q	R	S
Price	₹s. 60-80 lacs	₹s. 45-50 lacs	₹s. 20-25 lacs	₹s. 65-80 lacs	₹s. 35-45 lacs	₹s. 25-40 lacs	₹s. 20-30 lacs
Distance to office	< 5 km.	< 10 km.	> 20 km.	> 15 km.	< 2 km.	< 10 km.	< 5 km.
Place for morning walk	√	√	√	√	√	√	√
Recreation Club	√				√		√
Distance to shopping mail	Inside	> 25 km.	< 2 km.	Inside	< 5 km.	> 10 km.	> 20 km.
Car parking facility	√		√			√	√
Availability of ground floor flat		√				√	

A person is 'satisfied' if a project meets all three preferences.

36. Identify the project(s) where NONE of the 6 persons will be 'satisfied'.

A. M only
B. N only
C. P only
'D. N and P only
E. In all projects at least one person will be 'satisfied'.

37. Identify the project(s), where AT LEAST 3 of the 6 persons will be 'satisfied'.

A. M only
B. S only
C. Q and R only
D. M, Q and S only
E. M, Q and R only

38. The marketing managers of all the six projects have agreed to add a recreation club and a car parking facility to the projects. In this changed scenario identify projects where AT MOST 2 of the 6 persons will NOT be 'satisfied'.

A. N, Q and R only
B. P only
C. M and P only
D. N and P only
E. M, N and P only

Analyse the following caselet and answer the questions 39-41 that follow:

Purushottam Bhatnagar owns and operates a sweetshop Puru and Sons. He is about 60 J ears old and is eager to hand over the business to his sons Ratan and Pramod. He however, fears that his sons, fresh from college may not understand the tricks of the trade.

39. Purushottam sends a batch of sweets to the Police station across the street every day. Ratan construed it as a bribe and wanted to stop this practice.

    Which of the following arguments, IF TRUE, would BEST convince Ratan NOT to give up this practice?

    A. In the last three years, three attempts to burgle Puru and Sons were effectively foiled by the Police.

    B. Each policeman receives only two pieces of sweet, too small to be considered a bribe.

    C. The police in return send two policemen in mufti to mingle with the customers during rush hours to prevent pickpockets.

    D. Every day, Purushottam also sends a batch of sweets to the school next to the station, an orphanage nearby and the temple at the end of the street.

    E. Purushottam's competitor Uttampurush who runs a sweetshop in the same street and his neighbour Mahapurush who runs a samosa stall, both do similar things every day.

40. Purushottam's eldest son discovered that the shop repackaged sweets that were close to expiry and sold them at a discount under different names. These sweets usually get sold very fast. But his son was concerned about the possible consequences of this practice.'

    Purushottam was thinking of the following arguments to convince his son.

    1. These sweets are consumed the same day and therefore there is no cause for worry.
    2. Reduced prices give enough indication about the sweets to the customers.
    3. These products are preferred by those who cannot afford full price and in a way, this is a service done to them.
    4. In the past 30 years not a single person has reported ill because of consumption of these sweets.
    5. Repackaging and selling sweets is a common practice.

    Which combination of arguments below is MOST LIKELY to convince Ratan?

A. 1 and 3 B. I and 4 C. 2 and 3

D. 2 and 5 E. 4 and 5

41. Purushottam's younger son Pramod discovered that 10% of their customers whom Purushottam called privileged customers purchased sweets at prices fixed 10 years ago (which is significantly lower than the current prices). Purushottam told him, "This 10% are my core and loyal customers with whom I have personal connect and therefore they deserve this privilege". Pramod refuted his father's argument citing the following information.

1. These customers form the top 20% of the income bracket of the city.
2. These customers frequently purchase from other sweetshops at market prices.
3. None of them recognises and greets Purushottam at the shop or at anywhere else.
4. None of them was present at Pramod's marriage.
5. These customers actually buy sweets at Puru and Sons for others not part of the core and loyal customer group.

Which of the following combination of the above will MOST LIKELY convince Purushottam to charge market price to all?

A. 1 and 2 B. 2 and 4 C. 2 and 5

D. 3 and 4 E. 4 and 5

Analyse the following caselet and answer the questions 42-44 that follow:

Recently a private food testing agency reported the presence of a harmful chemical in Crunchy Chips, a product of a fast moving consumer goods giant. The report sparked a nationwide outcry.

42. Rajan Shekhawat, the CEO of the company, feared this incident might affect the company's image among consumers. Rajan had the following options:

1. Apologizing publicly for this inconvenience and immediately withdrawing the products from all stores.
2. Communicate 'the correct findings' to the public.
3. Hire a reputed independent testing agency to verify the claims of the report.
4. Establish internal mechanisms to prevent repetition of such incidences in future.
5. Give higher incentives to distributors and retailers for selling the company brands.

Trusted for Success

Which of the following would be the MOST APPROPRIATE ORDER of options for Raj an, starting from the immediate?

A. 3, 1,5 B. 3,2,4 C. 1,3,5

D. 1,2,5 E. 5,3,2

43. Mukesh Routray, a shopkeeper in a remote village was surprised to read in the newspaper, his only source of information, about harmful chemicals in Crunchy Chips. He had stocked a large quantity of Crunchy Chips for the forthcoming festive season. He also realized that people in his village are completely unaware of this controversy. He had the following options:

1. Sell the entire stock at a discount before the news spreads.
2. Destroy the entire stock and advise customers not to buy this product from other shops as well.
3. Donate the entire stock of Crunchy Chips to a local orphanage.
4. Inform customers about the controversy but understate its seriousness. /
5. Ignore the news and sell the stock at the forthcoming festive season as planned.
6. Explore the veracity of the report and then take decision.

If arranged from ethical to unethical which of the following is DEFINITELY the WRONG order?

A. 6,5,1 B. 6,1,4 C. 4,5,1

D. 2,4,3 E. 2,4, 1 .

44. An independent and trustworthy confidante of Rajan Shekhawat, the CEO of the company, informed him that one of their- main competitors had bribed the food testing agency to manipulate the report.

Which of the following actions will BEST help Crunchy Chips to bounce back?

A. Proclaim over the media that their product is completely safe.

B. Secretly hire a food testing agency to ascertain the quality of the competitor's product.

C. Hire another food testing agency to test and communicate the outcome to the consumers.

D. File a defamation case against the competitor for their alleged involvement in the conspiracy.

E. File a defamation case against the food testing agency.

Analyse the following caselet and answer the questions 45-47 that follow:

Nicky, Manoj and Benita are graduates from a top ranked B-school. They joined ABC corporation a year ago. ABC is known for its performance oriented culture. This is the first time the organization recruited from a top ranked B-school. They are part of a five member team with two others from lower ranked B-schools. Nicky, Manoj and Benita draw 40 per cent higher salaries than other team members. This team reports to Amelia Ganeshmurthi, a senior executive.

45. Amelia is disappointed with the performance of Nicky, Manoj and Benita. She came to know that ABC was not their first choice and they had spent the first ten months applying to other organizations. However, they have now started liking ABC and promised to do their best henceforth. Amelia has to rate their annual performance and decide about their future. She has the following choices:

    1. Fire them from ABC for insincerity and save the organization's time and money.
    2. Give them average ratings with a year to prove their worth and fire them from ABC if they fail to show significant progress.
    3. Impose a pay-cut of 15% since they have not delivered on the promise, but give them relatively high ratings.
    4. Give them relatively poor ratings with one year time to improve and fire them from ABC if they fail to show significant progress.
    5. Give them high ratings and give them a second chance to prove their worth.

    Which of the following options rank the above choices in the order of MOST APPROPRIATE to LEAST APPROPRIATE?

    A. 1,2,4 B. 2,1,4 C 4,2,5

    D. 4,3,1 E. 5,2,3

46. Recruiting Nicky, Manoj and Benita was part of a larger initiative to make the organization attractive to prospective employees. Recently Amelia's boss informally told her that the trio's perception of the organization might influence future recruitment from top B-schools. However, the trio had already expressed their unhappiness about the organization to Amelia. She suspected that her promotion due next year might depend on the trio!

    Which of the following is the BEST way for Amelia to deal with this situation?

    A. Henceforth, she should be lenient with the trio.
    B. She should promise the trio an early promotion if they can help her recruit good talent from top B-schools.
    C. Henceforth, she should occasionally invite the trio for dinner and informal outings.
    D. She should tell her boss that it is unfair to link her promotion to the trio's behaviour.

Trusted for Success

E. She should convey the trio's unhappiness to her boss.

47. Nicky's performance on the job is disappointing though she is considered a very helpful person outside the workplace helping her teammates and others in the organization with their personal needs e.g. finding a place to rent, a good place to get homely food etc. On the other hand, Manoj and Benita are performing well in their respective jobs and are perceived by their teammates as important to the team. But they are not interested in helping outside the workplace. Amelia has to decide the future of the trio. She has the following options:

1. Inform the higher authorities about Nicky's poor performance and ask them to take a call.
2. Send Nicky for a one month training earmarked for top performing employees.
3. Serve Nicky an ultimatum to improve within the next six months or get fired.
4. Even though they performed well, give Manoj and Benita average ratings because of their disinterest in helping outside workplace.
5. Give Manoj and Benita high ratings based on their performance.

Which of the following combination of above options will be the MOST APPROPRIATE?

A. I and 5 B. 2 and 4 C. 2 and 5

D. 3 and 4 E. 3 and 5

Analyse the following caselet and answer the questions 48-49 that follow:

Geetha Gawde can cultivate up to 6 crops a year. Crop A and B are ready for harvest in 2 months; crop C and D in 3 months, and crop E and F in 4 months. Crop A can be cultivated from January to June; crop B can be cultivated from April to September; crop C can be cultivated from May to December; crops D as well as E can be cultivated from August to December, and crop F from November to May. If Geetha plans a change of crop the soil should be left fallow for one month; however, if the same crop is sown no fallow time is ' needed. Sowing takes place only at the beginning of a month. Geetha can only harvest a maximum of 1000 units of any crop at any point in time. The production cost per unit (incurred at the time of sowing) and price per unit of crop are as follows:

Crop	Production cost per unit crop (in USD)	Price per unit crop (in USD)
A	20	60
B	5	55
C	25	70
D	15	75
E	5	65
F	35	75

For Geetha soil preparation does not incur any cost. If a crop is abandoned before the scheduled harvesting, she gets no money. Geetha is preparing a cropping schedule to maximize her annual profits (i.e. price - cost). She plans to replicate the schedule in the coming years.

48. Which of the following would DEFINITELY be a part of the ideal schedule?

A. Cultivate crop B in August or September.

B. Cultivate crop B from April to September.

C. Do not cultivate any crop in August but cultivate crop D in September.

D. Cultivate crop D or crop E in August or September.

E. Do not cultivate any crop in August; but cultivate crop D or crop E in September.

49. Which of the following schedules would maximize her annual profit while minimising the costs, if Geetha decides NOT to repeat a crop in a calendar year?

A. Crops A, B and E

B. Crops B,D and F

C. Crops B, D, E and

D. Crops C,D and F

E. Crops A, B, D or E

Trusted for Success

Section III: QUANTITATIVE ABILITY AND DATA INTERPRETATION

50.

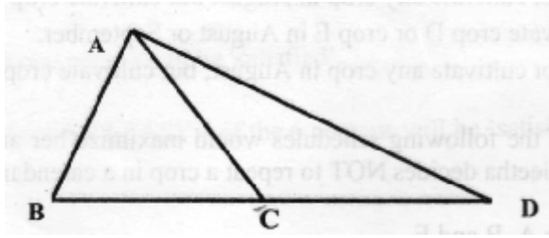

In the figure below, AB = AC = CD. If ∠ADB = 20°, what is the value of ∠BAD?

A. 40° B. 60° C. 70°

D. 120° E. 140°

51. In an amusement park along with the entry pass a visitor gets two of the three available rides (A, B and C) free. On a particular day 77 opted for ride A, 55 opted for B and 50 opted for C; 25 visitors opted for both A and C, 22 opted for both A and B, while no visitor opted for both B and C. 40 visitors did not opt for ride A or B, or both. How many visited with the entry pass on that day?

A. 102 B. 115 C. 130

D. 135 E. 150

52.

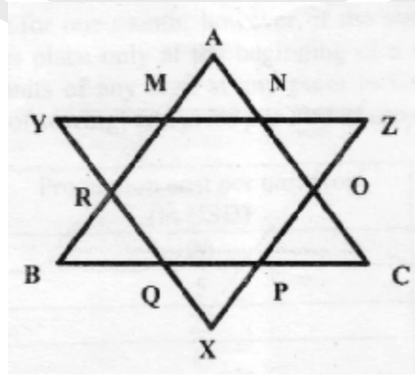

ΔABC and ΔXYZ are equilateral triangles of 54 cm sides. All smaller triangles like ΔANM, ΔOCP, ΔQPX etc. are also equilateral triangles. Find the area of the shape MNOPQRM.

A. $243\sqrt{3}$ sq. cm. B. $486\sqrt{3}$ sq. cm.

C. $729\sqrt{3}$ sq. cm.

D. $4374\sqrt{3}$ sq. cm.

E. None of the above

53. Akhtar plans to cover a rectangular floor of dimensions 9.5 meters and 11.5 meters using tiles. Two types of square shaped tiles are available in the market. A tile with side 1 meter costs Rs.100 and a tile with side 0.5 meters costs Rs. 30. The tiles can be cut if required. What will be the minimum cost of covering the entire floor with tiles?

A. 10930 B. 10900 C. 11000

D. 10950 E. 10430

54. Anita, Biplove, Cheryl, Danish, Emily and Feroze compared their marks among themselves. Anita scored the highest marks, Biplove scored more than Danish. Cheryl scored more than at least two others and Emily had not scored the lowest.

Statement I: Exactly two members scored less than Cheryl. Statement II: Emily and Feroze scored the same marks.

Which of the following statements would be sufficient to identify the one with the lowest marks?

A. Statement I only.

B. Statement II only.

C. Both Statement I and Statement II are required together.

D. Neither Statement I nor Statement II is sufficient.

E. Either Statement I or Statement II is sufficient.

55. Rani bought more apples than oranges. She sells apples at Rs. 23-apiece and makes 15% profit. She sells oranges at Rs. 10 apiece and makes 25% profit. If she gets Rs. 653 after selling all the apples and oranges, find her profit percentage.

A. 16.8% B. 17.4% C. 17.9%

D. 18.5% E. 19.1%

56. Consider the set of numbers $\{1, 3, 3^2, 3^2, \ldots\ldots, 3^{100}\}$. The ratio of the last number and the sum of the remaining numbers is closest to :

A. 1 B. 2 C. 3

D. 50 E. 99

57. f is a function for which f(1) = 1 and f(x) = 2x + f(x - 1) for each natural number x $\geq$ 2. Find f(31).

A. 869 B. 929 C. 951

D. 991 E. None of the above

58. Two numbers in the base system B are 2061b and 601b. The sum of these two numbers in decimal system is 432. Find the value of 1010b in decimal system.

A. 110 B. 120 C. 130

D. 140 E. 150

59. A water tank has M inlet pipes and N outlet pipes. An inlet pipe can fill the tank in 8 hours while an outlet pipe can empty the full tank in 12 hours. If all pipes are left open simultaneously, it takes 6 hours to fill the empty tank. What is the relationship between M and N?

A. M:N=1:1 B. M:N = 2:1

C. M:N = 2:3 D. M:N = 3:2

E. None of the above

60. Company ABC starts an educational program in collaboration with Institute XYZ. As per the agreement, ABC and XYZ will share profit in 60:40 ratio, the initial investment of Rs. 100,000 on infrastructure is borne entirely by ABC whereas the running cost of Rs. 400 per student is borne by XYZ. If each student pays Rs. 2000 for the program find the minimum number of students required to make the program profitable, assuming ABC wants to recover its investment in the very first year and the program has no seat limits.

A. 63 B. 84 C. 105

D. 157 E. 167

61.

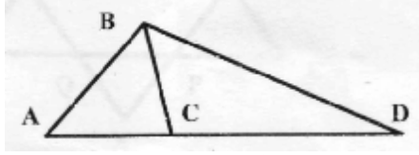

Study the figure below and answer the question:

Four persons walk from Point A to Point D following different routes. The one following ABCD takes 70 minutes. Another person takes 45 minutes following ABD. The third person takes 30 minutes following route ACD. The last person takes 65

minutes following route ACBD. If all were to walk at the same speed, how long will it take to go from point B to point C?

A. 10min.
B. 20min.
C. 30min.
D. 40min.
E. Cannot be answered as the angles are unknown.

62. Each day on Planet M is 10 hours, each hour 60 minutes and each minute 40 seconds. The inhabitants of Planet M use 10 hour analog clock with an hour hand, a minute hand and a second hand. If one such clock shows 3 hours 42 minutes and 20 seconds in a mirror what will be the time in Planet M exactly after 5 minutes?

A. 6 hours 18 minutes 20 seconds
B. 6 hours 22 minutes 20 seconds
C. 6 hours 23 minutes 20 seconds
D. 7 hours 17 minutes 20 seconds
E. 7 hours 23 minutes 20 seconds

63. a, b, c are integers. $|a| \neq |b| \neq |c|$ and $-10 \leq a, b, c \leq 10$. What will be the maximum possible value of $[abc - (a + b + c)]$?

A. 524
B. 693
C. 731
D. 970
E. None of the above

64. A square piece of paper is folded three times along its diagonal to get an isosceles triangle whose equal sides are 10 cm. What is the area of the unfolded original piece of paper?

A. 400 sq. cm.
B. 800sq. cm.
C. $800\sqrt{2}$ sq. cm.
D. 1600 sq. cm.
E. Insufficient data to answer

65. The difference between the area of the circumscribed circle and the area of the inscribed circle of an equilateral triangle is 2156 sq. cm. What is the area of the equilateral triangle?

A. $686\sqrt{3}$
B. 1000
C. $96\sqrt{2}$
D. $650\sqrt{3}$
E. None of the above

66.

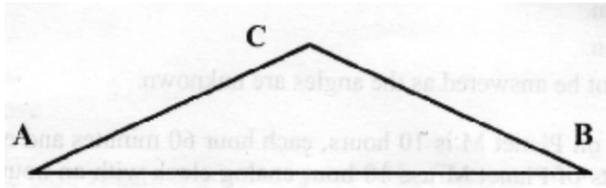

A person standing on the ground at point A saw an object at, point B on the ground at a distance of 600 meters. The object started flying towards him at an angle of 30° with the ground. The person saw the object for the second time at

point C flying at 30° angle with him. At point C, the object changed direction and continued flying upwards. The person saw the object for the third time when the object was directly above him. The object was flying at a constant speed of 10 kmph.

Find the angle at which the object was flying after the person saw it for the second time. You may use additional statement(s) if required.
Statement I: After changing direction the object took 3 more minutes than it had taken before.
Statement 11: After changing direction the object travelled an additional $200\sqrt{3}$ meters. Which of the following is the correct option?

A. Statement I alone is sufficient to find the angle but statement II is not.

B. Statement II alone is sufficient to find the angle but statement I is not.

C. Statement I and Statement II are consistent with each other.

D. Statement I and Statement II are inconsistent with each other.

E. Neither Statement I nor Statement II is sufficient to find the angle.

67. For two positive integers a and b, if $(a+b)^{(a+b)}$ is divisible by 500, then the least possible value of $a \times b$ is:

A. 8 B. 9 C. 10

D. 12 E. None of the above

68. Pradeep could either walk or drive to office. The time taken to walk to the office is 8 times the driving time. One day, his wife took the car making him walk to office. After walking 1 km, he reached a temple when his wife called to say that he can now take the car. Pradeep figured that continuing to walk to the office will take as long as walking back home and then driving to the office. Calculate the distance between the temple and the office.

A. 1 B. 7/3 C. 9/7

D. 16/7 E. 16/9

69. If a, b and c are 3 consecutive integers between - 10 to + 10 (both inclusive), how many integer values are possible for the expression $\frac{a^3+b^3+c^3+3abc}{(a+b+c)^2}$?

A. 0 B. 1 C. 2

D. 3 E. 4

70.

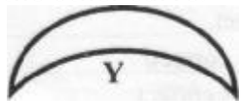

In the figure below, two circular curves create 60° and 90° angles with their respective centres. If the length of the bottom curve Y is 10π, find the length of the other curve.

A. $15\pi/\sqrt{2}$ B. $20\pi\sqrt{\frac{2}{3}}$ C. $60\pi\sqrt{2}$

D. 20π/3 E. 15π

71. ABCD is a quadrilateral such that AD= 9 cm, BC = 13 cm and ∟DAB = ∟BCD = 90°. P and Q are two points on AB and CD respectively, such that DQ: BP = 1:2 and DQ is an integer. How many values can DQ take, for which the maximum possible area of the quadrilateral PBQD is 150 sq. cm?

A. 14 B. 12 C. 10

D. 9 E. 8

Study the data given in the table below and answer the questions 72-74 that follow:

Region Shop Type	North	East	West	South	All India
Grocers	34.7	32	32.2	30.2	32.4
Pan Bidi	7.1	21.2	13.1	19.1	14.6
Food Shops	11.8	7.9	14.8	12	11.6
General stores	12.4	9.1	12	6.6	10.1
Electrical Hardware	8.3	5.6	7.7	5.7	6.7
Chemists	6	5.8	5	5.7	5.7
Cosmetic Stores	3.8	3.6	3.3	3.9	3.7
Others	15.8	14.8	12	16.8	15.2
Total	100	100	100	100	100

All figures are in percentage

Based on a survey of 'shop types' Kamath categorized Indian states into four geographical regions as shown in the table above. His boss felt that the categorization was inadequate since important labels were missing. Kamath argued that no further labels are required to interpret the data.

72. A consultant observing the data made the following two inferences:

Inference I: The number of Grocers per-thousand-population is the highest in North India.
Inference II: The number of Cosmetic per-thousand-population is the highest in South India.
Which of following options is DEFINITELY correct?

A. Inference I alone is correct.

B. Inference II alone is correct.

C. Either of the inferences is correct.

D. Neither of the inferences is correct.

E. Inference I will be correct only if inference II is correct.

73. The average size of Food Shops in East India was twice that of Food Shops in West India.
Which of the following CANNOT be inferred from the above data?

A. As far as 'Food Shops' are concerned, customers in East India prefer spatial surroundings compared to customers in the West India.

B. As far as 'Food Shops' are concerned. Rentals are very high in West India compared to East India.

C. The ratio of customers buying from 'Food Shops' in East India to customers buying from 'Food Shops' in West India is 15.8: 11.8.

D. There are 740 'Food Shops' in West India.

E. There are 240 'Food Shops' in South India.

74. Bala collected the same data five years after Kamath, using the same categorization. His data is presented below:

	North	East	West	South	All India
Grocers	30	32	32.2	40	32.4
Pan Bidi	7.1	25	13.1	19.1	14.6
Food Shops	4	7.9	14.9	12	11.6
General stores	12.4	9.1	12	7	10.1
Electrical	15	5.8	7.6	5.7	6.7
Chemists	7	5.8	5	5.7	5.7
Cosmetic Stores	3.9	3.6	3.2	3.9	3.7
Others	20.6	10.8	12	6.6	15.2
Total	100	100	100	100	100

Which of the following statements can DEFINITELY be concluded?

A. In the last four years the number of .Electrical hardware shop types has increased in North India.

B. In the last four years the number of Grocers shop types has increased in South India.

C. For the last four years in All India the number of Chemists shop types has remained constant.

D. In the four years in East India the number of 'others' shop type has decreased.

E. As per the new survey conducted Pan Bidi shops in East India are next only to Grocers.

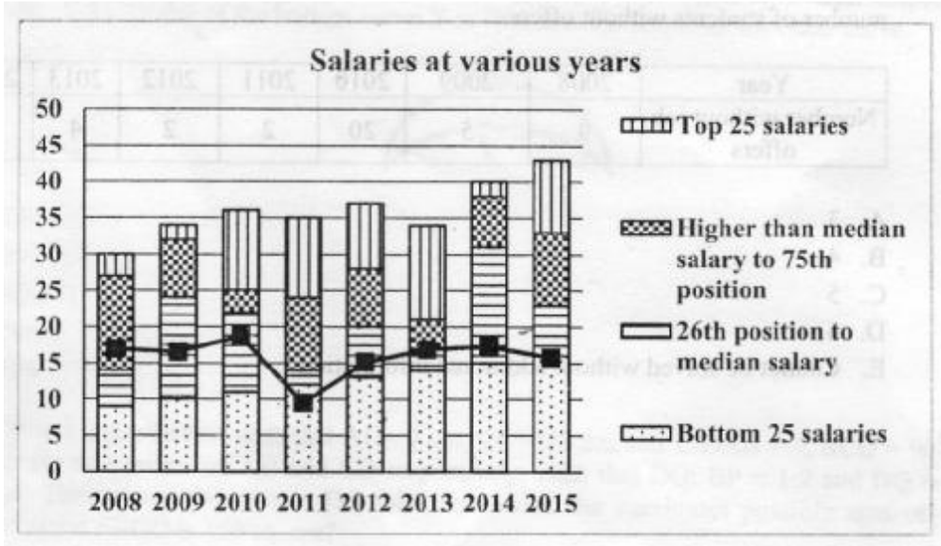

Study the graph below and answer the questions 75-78 that follow:

This graph depicts the last eight years' annual salaries (in Rs. lacs.) offered to students during campus placement. Every year 100 students go through placement process. However, at least one of them fails to get placed. The salaries of all unplaced students are marked zero and represented in the graph.

The bold line in the graph presents Mean salaries at various years.

75. In which year were a maximum number of students offered salaries between ₹s. 20 to ₹s. 30 lacs (both inclusive)?

A. 2008 B. 2009 C. 2010

d. 2012 E. Cannot be determined

76. Identify the years in which the annual median salary is higher by at least 60% than the average salary of the preceding year?

A. 2009, 2010 B. 2012, 2014

C. 2009, 2010, 2012 D. 2009, 2012, 2014

E. 2009,2010,2012,2014

77. Identify the number of years in which the difference between the average salaries of the top 25% and the bottom 25% is more than ₹s. 20 lacs:

A. 0 B. 1 C. 2

D. 3 E. 4

78. If the average salary is computed excluding students with no offers, in how many years will the new average salary be greater than the existing median salary? Refer the table below for number of students without offers.

Year	2008	2009	2010	2011	2012	2013	2014	2015
Number without job offers	9	5	20	2	2	4	15	2

A. 3

B. 4

C. 5

D. 6

E. Cannot be solved without additional information.

Trusted for Success

Part B : GENERAL KNOWLEDGE

1. In percentage terms, which Indian state has the highest forest cover?

   A. Madhya Pradesh
   B. Harit Pradesh
   C. Nagaland
   D. Arunachal Pradesh
   E. Jammu and Kashmir

2. Meghnad Saha was a famous:

   A. Historian
   B. Economist
   C. Painter
   D. Novelist
   E. Physicist

3. Read the following statements:

   1. Russia supports President Assad of Syria.
   2. Saudi Arabia opposes President Assad of Syria.
   3. Iran supports President Assad.
   4. The United States support President Assad.

   Which of the above statements are true?

   A. 1 and 2 only
   B. 1, 2 and 3 only
   C. 1, 2, 3 and 4
   D. 2 and 3 only
   E. 2, 3 and 4 only

4. Angus Deaton is a famous:

   A. Economist
   B. Physicist
   C. Writer
   D. Historian
   E. Painter

5. Which of the following is not a conglomerate?

   A. Reliance
   B. ITC
   C. TCS
   D. Adani
   E. Murugappa

6. Which of the following is the closest country to Antarctica?

A. Argentina B. Brazil C. South Africa

D. Australia E. New Zealand

7. The "New Horizon" was in news in 2015. It refers to:

A. Award winning book B. Business Consulting Company

C. Mission to Pluto D. Business Magazine

E. Award winning Oscar film

8. The Islands that are under dispute of ownership between Japan and China are:

A. Osaka Islands B. Muntheetu Islands

C. South China Islands D. Senkaku Islands

E. None of the above

9. The Inuit Paradox:

A. is a place in the article circle near Greenland.

B. is that the Inuits eat a lot of fat and hardly any fruits and are still very healthy.

C. is that the Inuits eat anything that moves but spare the reindeer.

D. is that the Inuits have very little exposure to the Sun but suffer no deficiency from Vitamin D.

E. is a Glacier that looks like a circle from a distance but is actually a rectangle.

10. Takata Corporation was in the news recently because it:

A. was involved in airbag recalls.

B. was the chief aide to Shinzo Abe who promised to revive the economy.

C. was the Commander in Chief of the Japanese army accused by critics of war mongering.

D. was the second largest seller of phones in China.

E. was the name of a band that fuses Japanese and American music.

11. Which Sea lies to the west of Yemen and Saudi Arabia?

ims Trusted for Success

A. The Gulf of Aden
B. Gulf of Oman
C. Red Sea
D. Black Sea
E. Persian Gulf

12. In the budget Estimates of 2015-16:

A. Non-planned expenditure was more than revenue receipts
B. Revenue receipts were higher than non-planned expenditure
C. Planned expenditure was higher than Non-planned Expenditure
D. Fiscal Deficit was lower than Revenue deficit
E. Total expenditure was 20% higher than Total Receipts

13. Consider the following statements:

1. Sinai is a part of Egypt.
2. Sinai is in Asia.
3. Sinai is in Africa.
4. Russian plane was downed in Sinai in November 2015.

Which of the above statements are true?

A. 1 and 3 only
B. 1, 2 and 4 only
C. 1, 3 and 4 only
D. 2 and 4 only
E. 3 and 4 only

14. In 2015, which country was ranked number one as "as best place to do business in"?

A. U.S.A
B. New Zealand
C. Singapore
D. Hong Kong
E. India

15. Perumal Murugan is a(n):

A. Writer
B. Painter
C. Journalist
D. Actor
E. Director

16. Plasmodium Vivax causes:

A. Typhoid B. Malaria C. AIDS
D. Syphilis E. Bird Flu

17. Pilatus PC-7 is a(n):

A. frigate B. aircraft carrier C. ship
D. submarine E. aircraft

18. Which of the following commodity is not rightly matched with its country, if 'right match' is considered as one of the top five producers of that commodity?

A. Oat: Russia B. Wheat: United States
C. Apple: China D. Carrot: India
E. Rice : Indonesia

19. Which of the following countries has the lowest External Debt?

A. United Kingdom B. France C. USA
D. India E. China

20. Which of the following city is not related to the automobile industry?

A. Dharwad B. Lucknow C. Jamshedpur
D. Pithampur E. Itanagar

21. Elon Musk is closely associated with:

A. Google B. GM C. Volkswagen
D. Tesla E. Apple

22. Raspberry PI is a:

A. computer sized credit card B. former name of iMac
C. credit card sized dessert D. credit card swiping machine
E. credit card sized computer

Trusted for Success

23. Which of the following films is not associated with Christopher Nolan:

A. Interstellar B. Matrix C. Memento

D. Inception E. Prestige

24. Timbuktu is:

A. A city in China B. A fictional city

C. A form of expression D. A city in Mongolia

E. city in Mali

25. RuPay is related to:

A. Rural Payment of Wages office of India

B. National association for facilitation of Rural Payments

C. National Payments Corporation of India

D. Russia Pay, a Russian competitor of Paypal

E. Rustic Poetry, an Annual Festival held in Jaipur, India ^,

Part B : ESSAY

Write an essay on the following topic:

"Technology and nature are natural enemies."